Organic Compounds

Find the pieces (**monomers**) that make up a CARBOHYDRATE, a LIPID (FAT), a PROTEIN, AND a NUCLEIC ACID (**polymers**).

G
L
Y
C
E
R
O
L

5- Carbon Sugar

C_6 H_{12} O_6

Peptide Bond

AA

FATTY ACID

Chemical Bond

$C_6 H_{12} O_6$

Peptide Bond

Peptide Bond

FATTY ACID

$C_6 H_{12} O_6$

Phosphate

Nitrogen Base

AA

$C_6 H_{12} O_6$

Chemical Bond

AA

F
A
T
T
Y

A
C
I
D

AA

$C_6 H_{12} O_6$