1.

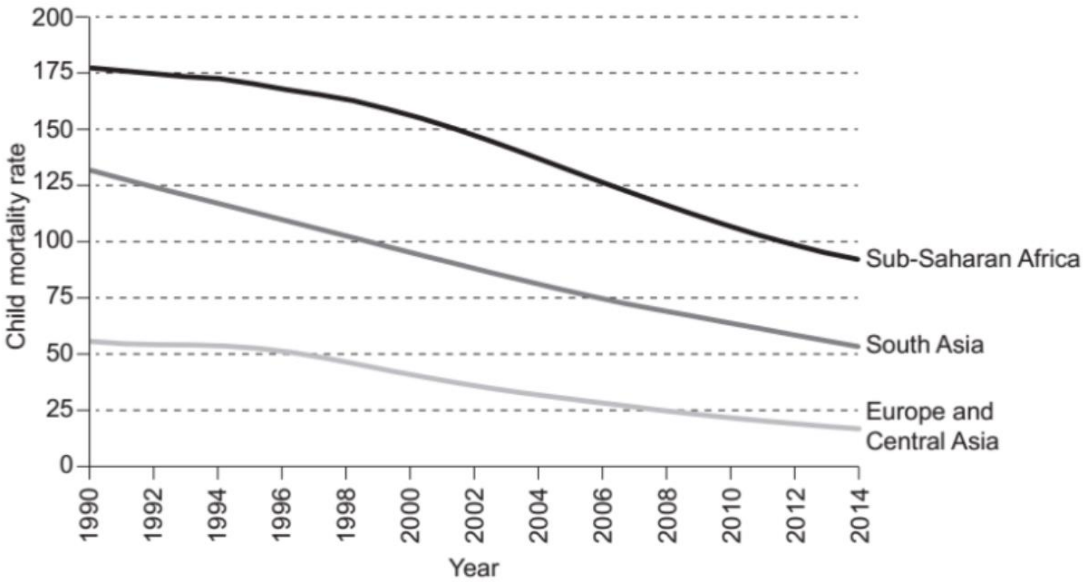

The graph shows the changes in child mortality rates for selected regions of the world since 1990.

[Source: adapted from http://blogs.worldbank.org (1990)]

a. State what the infant mortality rate measures. [2]

b. Describe the trend in child mortality shown on the graph for Europe and Central Asia. [2]

c. Suggest **two** reasons for the trend in child mortality since 1990 in Sub-Saharan Africa. [2+2]

2.

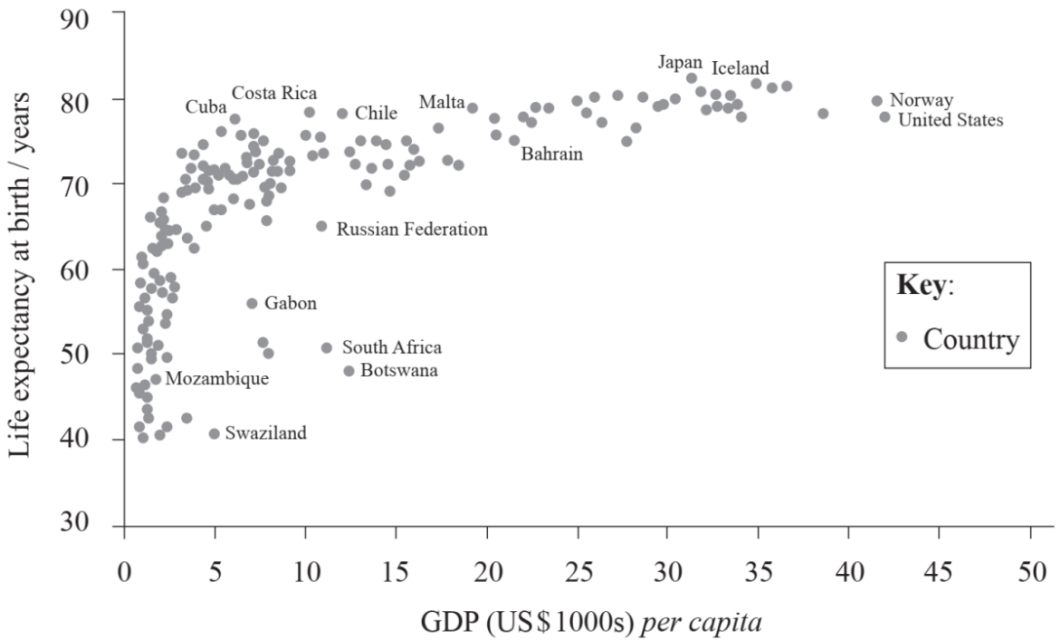

The graph below shows the relationship between GDP per capita, ***which indicates the economic development level*** and life expectancy at birth for a number of countries in 2010.

[*The Spirit Level*, Richard Wilkinson and Kate Pickett, The Equality Trust, 2009]

a. Describe the relationship shown on the graph. *[4]*

b. Suggest **two** possible reasons for the relationship described in (a). *[2+2]*

3.

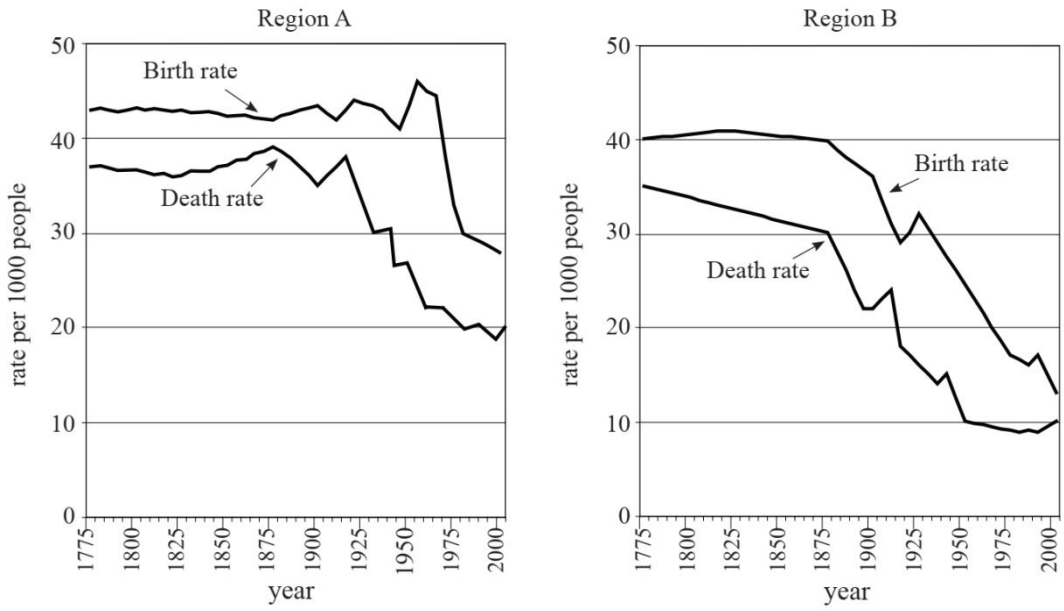

The diagrams show the changes in birth and death rates for Region A and Region B for the period from 1775 to 2000.

a. With the aid of a diagram, describe the changes in the total population for Region A over the period from 1775 to 2000. [2+3]

b. Suggest reasons for the death rates in Region B over the period from 1775 to 2000. [5]