Assignment 3

(3)

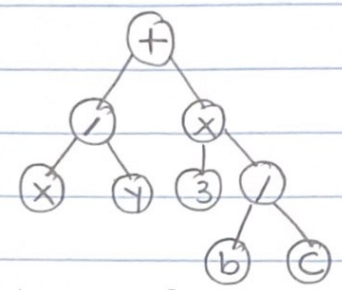

a) Inorder traversal is: x/y + 3 * b/c

b)

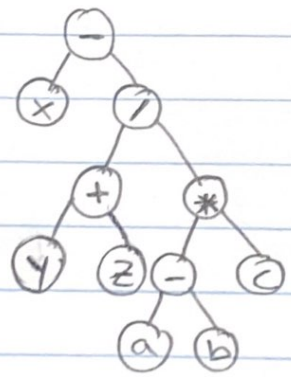

Postorder traversal is: xyz+ab-c*/-

c)

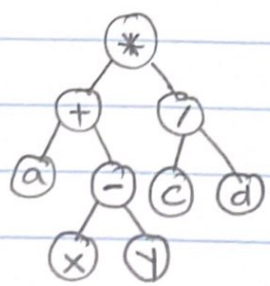

Preorder traversal is: * + a - xy / cd

(4)

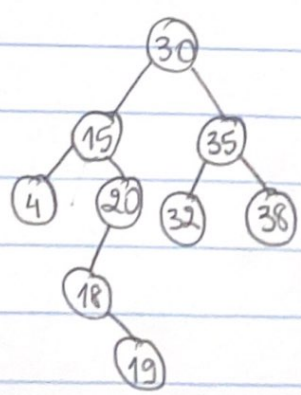