Geometry EOC Practice Test

MA.912.G.1.1

1. Kelvin is at his house located at (3, 4) on a coordinate plane and walks to the store located at (1, 0). The store is located exactly half way between Kelvin's house and Mitch's house. To the nearest tenth, what is the distance between Kelvin's house and Mitch's house?

   A. 4.2
   B. 4.5
   C. 5.7
   D. 8.9

2.

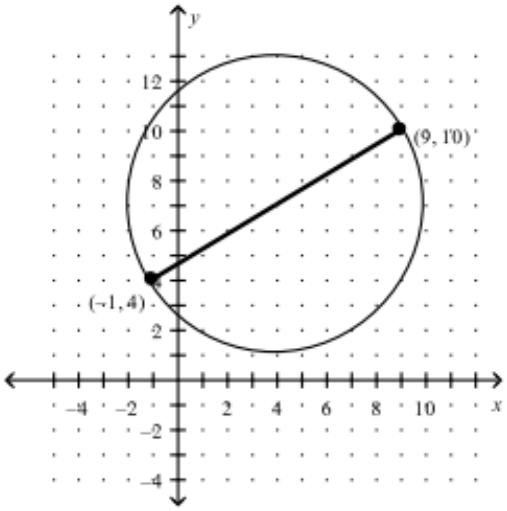

A circular sidewalk is being constructed around the perimeter of a local park. A brick pathway will be added through the diameter of the circle as shown on the coordinate plane below, and a tree will be planted in the sidewalk at the center of the circle. What is the *x-coordinate* where the tree will planted?

MA.912.G.1.3

3.

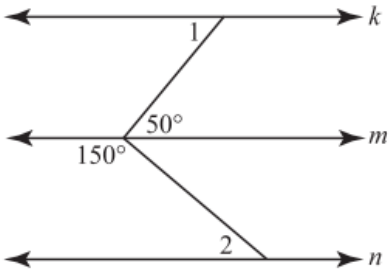

In the figure below, lines k, m, and n are parallel.

What is the sum of $m\angle 1$ and $m\angle 2$?

   A. 80°
   B. 100°
   C. 180°
   D. 200°

MA.912.G.2.2

4. What regular polygon has an exterior angle that measures 60 degrees?

   A. Square
   B. Regular hexagon
   C. Regular pentagon
   D. Equilateral triangle

MA.912.G. 6.6

5.

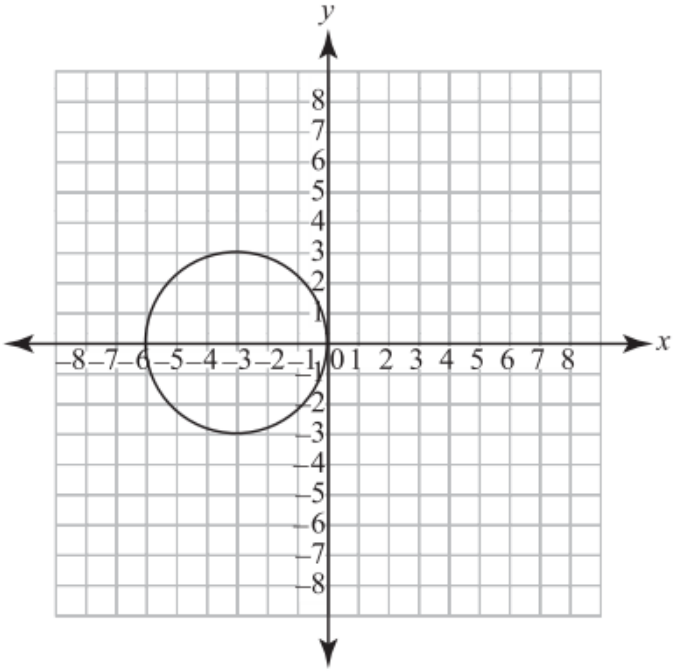

Which is the equation of the circle shown below?

   A. $(x-3)^2 + y^2 = 3$
   B. $(x-3)^2 + y^2 = 9$
   C. $(x+3)^2 + y^2 = 3$
   D. $(x+3)^2 + y^2 = 9$

MA.912.G.7.5

6. A solid-glass sphere is cast with a radius of $30\ cm$. What is the volume, to the nearest whole number, of this sphere?

   A. $3{,}768\ cm^3$
   B. $63{,}585\ cm^3$
   C. $113{,}040\ cm^3$
   D. $339{,}120\ cm^3$

MA.912.G.3.3

7.

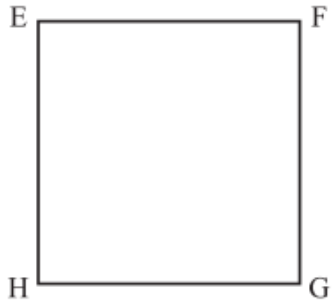

You are trying to prove that quadrilateral $EFGH$ is a square. You have already proven that all four sides are congruent.

Which statement, if true, would prove that $EFGH$ is a square?

A. The diagonals are congruent.
B. The opposite sides are congruent.
C. The opposite angles are congruent.
D. The adjacent angles are supplementary.

MA.912.G.2.4

8.

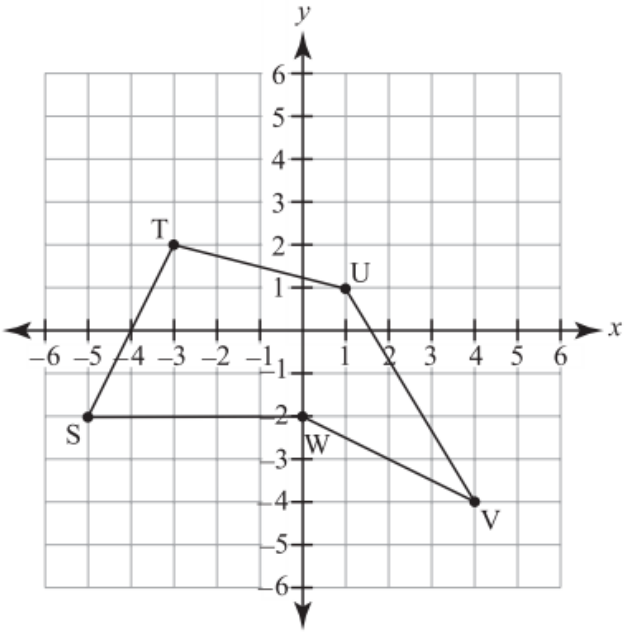

Polygon $STUVW$ is shown below.

After polygon $STUVW$ is reflected across the y-axis, what are the coordinates of S', the image of point S after the transformation?

A. $(-5, -2)$
B. $(-5, 2)$
C. $(5, -2)$
D. $(5, 2)$

MA.912.T.2.1

9.

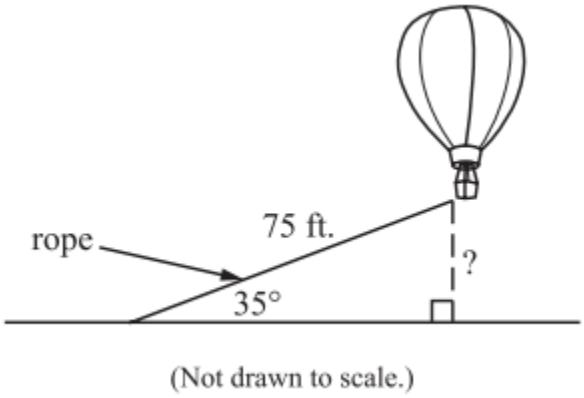

A rope is tied to the bottom of a hot air balloon as shown below. The rope makes an angle of $35°$ with the ground and is $75\ ft.$ long. How far is the bottom of the balloon from the ground to the nearest foot?

A. $43\ ft.$
B. $53\ ft.$
C. $61\ ft.$
D. $131\ ft.$

MA.912.T.2.1

10.

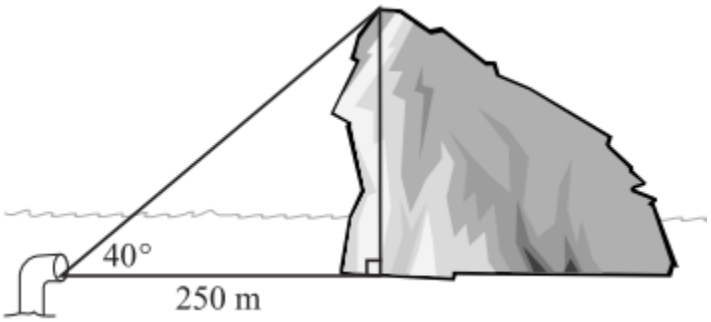

The captain of a submarine views an iceberg from his periscope, as shown in the figure below.

What is the height of the iceberg to the nearest meter?

A. $161\ m$
B. $192\ m$
C. $210\ m$
D. $298\ m$

MA.912.G.2.5

11.

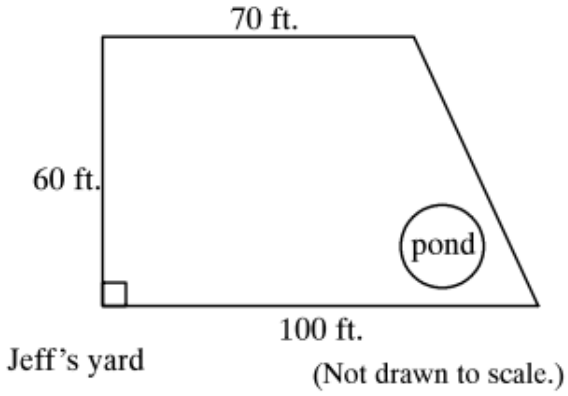

Below is a drawing of Jeff's yard. There is a circular fish pond near one corner. The diameter of the pond is 12 ft. How many square feet of grass are necessary to cover everything except the pond in Jeff's yard?

A. $4{,}648\ ft^2$
B. $4{,}987\ ft^2$
C. $5{,}548\ ft^2$
D. $5{,}887\ ft^2$

MA.912.D.6.2

12. What is the converse of this statement?
$If\ a\ road\ sign\ is\ red, then\ it\ is\ a\ stop\ sign.$

A. If a road sign is a stop sign, then it is red
B. If a road sign is not a stop sign, then it is not red.
C. If a road sign is not red, then it is not a stop sign.
D. If a stop sign is red, then it is a road sign.

MA.912.G.6.5

13.

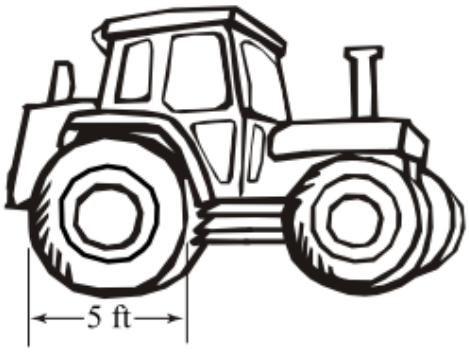

The diameter of a tractor tire is 5 feet. Rounded to the nearest hundredth, how far will the tractor move when the wheel rotates once?

A. $7.85\ ft.$
B. $15.70\ ft.$
C. $19.63\ ft.$
D. $78.50\ ft.$

MA.912.G.1.3

14.

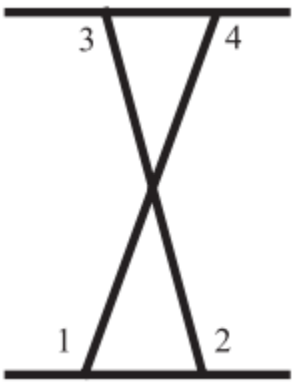

An engineer designed a steel beam, shown below. The horizontal parts that form the top and bottom are parallel. To build the cross pieces, the engineer needs to know the measure of the angles shown. The measure of $\angle 1 = 110$ degrees and $m\angle 2 = 105$ degrees. What are the measures of $\angle 3$ and $\angle 4$?

A. $m\angle 3 = 70°, m\angle 4 = 65°$
B. $m\angle 3 = 65°, m\angle 4 = 70°$
C. $m\angle 3 = 110°, m\angle 4 = 105°$
D. $m\angle 3 = 105°, m\angle 4 = 110°$

MA.912.G.3.4

15.

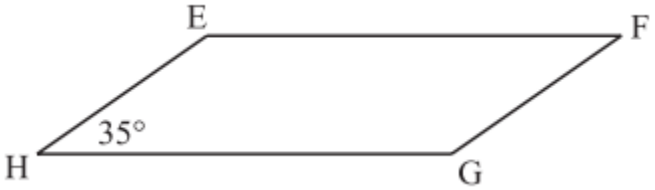

What is the measure of $\angle E$ in the parallelogram below?

A. $35°$
B. $55°$
C. $145°$
D. $155°$

MA.912.G.2.3

16. A meter stick is held perpendicular to the ground. It forms a shadow that is $1.8\ m$ long. At the same time, a flagpole forms a shadow that is $7.2\ m$ long. How tall is the flagpole?

A. $0.25\ m$
B. $4\ m$
C. $9\ m$
D. $12.96\ m$

MA.912.G.2.2

17.

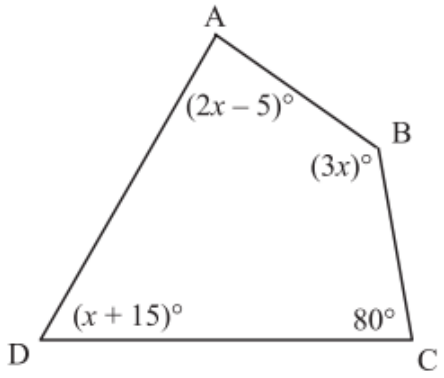

Figure $ABCD$ below is a quadrilateral. What is the value of x?

A. 15
B. 40
C. 45
D. 65

MA.912.G.2.3

18.

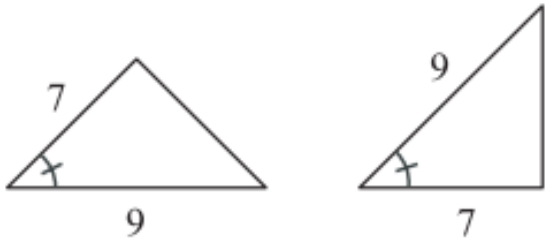

Which theorem can be used to show that the two triangles below are congruent?

A. AAA
B. ASA
C. SAS
D. SSS

MA.912.G.7.7

19.

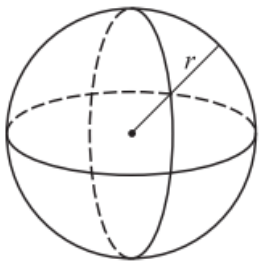

The surface area of the sphere below is $4\pi^2$. If the radius were to be divided by 2, how would the surface area be affected?

A. The surface area would be 16 times smaller.
B. The surface area would be 8 times smaller.
C. The surface area would be 4 times smaller.
D. The surface area would be 2 times smaller.

MA.912.G.5.4

20.

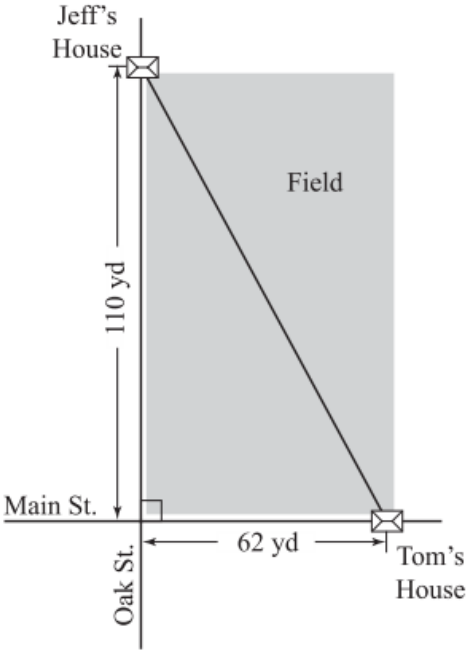

Jeff lives on Oak Street, and Tom lives on Main Street.

How much farther, to the nearest yard, is it for Tom to walk down Main Street and turn on Oak Street to get to Jeff's house than if he travels the shortest distance between the houses through an empty field?

A. $46\ yd$
B. $48\ yd$
C. $126\ yd$
D. $172\ yd$

MA.912.G.7.7

21.

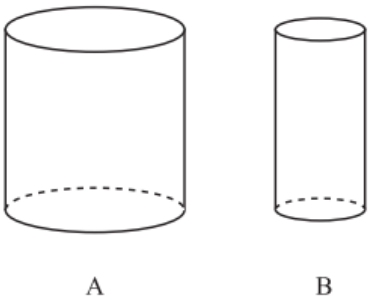

Cylinders A and B have the same height. The radius of cylinder A is twice the radius of cylinder B.

How does the volume of cylinder A compare to the volume of cylinder B?

A. Cylinder A has $\frac{1}{2}$ the volume of cylinder B.
B. Cylinder A has twice the volume of cylinder B.
C. Cylinder A has 4 times the volume of cylinder B.
D. Cylinder A has 8 times the volume of cylinder B.

MA.912.G.5.4

22.

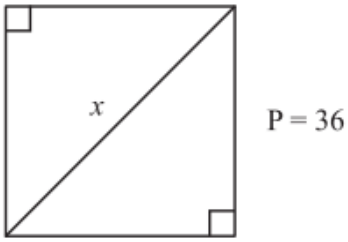

The perimeter of the square below is 36. What is the length of the diagonal, x?

A. 6
B. 9
C. $6\sqrt{2}$
D. $9\sqrt{2}$

MA.912.G.2.4

23.

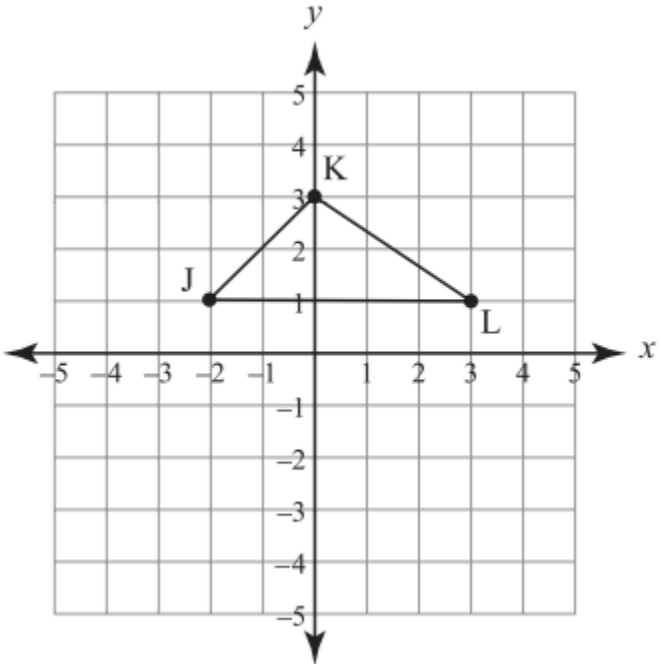

Triangle JKL is translated 4 units left and 5 units up. What are the coordinates of the image of point J?

A. $(2, 6)$
B. $(3, -3)$
C. $(-6, 6)$
D. $(-2, 6)$

MA.912.G.1.3

24.

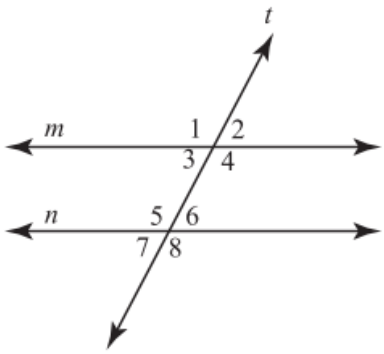

Two parallel lines, m and n, are cut by a transversal, t, as shown in the figure below.

If $m\angle 2 = 2x + 7$ and $m\angle 7 = 3x - 13$, what is the measure of $\angle 7$?

A. 20
B. 37
C. 47
D. 133

MA.912.G.3.4

25. The following information is known about the quadrilateral $ABCD$:

- $\overline{BC}$ is parallel to $\overline{AD}$.
- $\overline{AB}$ is not congruent to $\overline{CD}$.
- $\angle CDA$ is a right angle.

Which must be true of quadrilateral $ABCD$?

A. $ABCD$ is a rhombus.
B. $ABCD$ is a rectangle.
C. $ABCD$ is a trapezoid.
D. $ABCD$ is a parallelogram.

MA.912.G.2.5

26. How much paper is needed to cover a rectangular bulletin board that is 29 in. wide and 37 in. high?

A. $132\ in^2$
B. $536.5\ in^2$
C. $957\ in^2$
D. $1{,}073\ in^2$

MA.912.G.2.5

27.

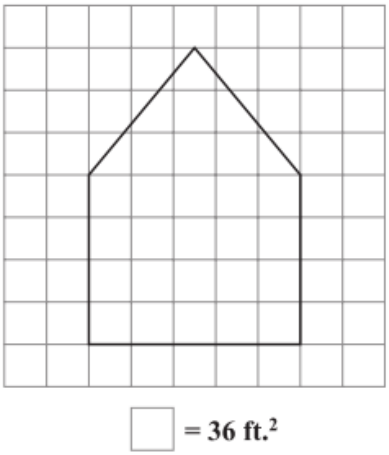

A scale drawing of the side of a house is shown below. What is the best estimate of the area of the side of the house?

A. $700\ ft^2$
B. $850\ ft^2$
C. $1{,}000\ ft^2$
D. $1{,}250\ ft^2$

MA.912.G.2.4

28.

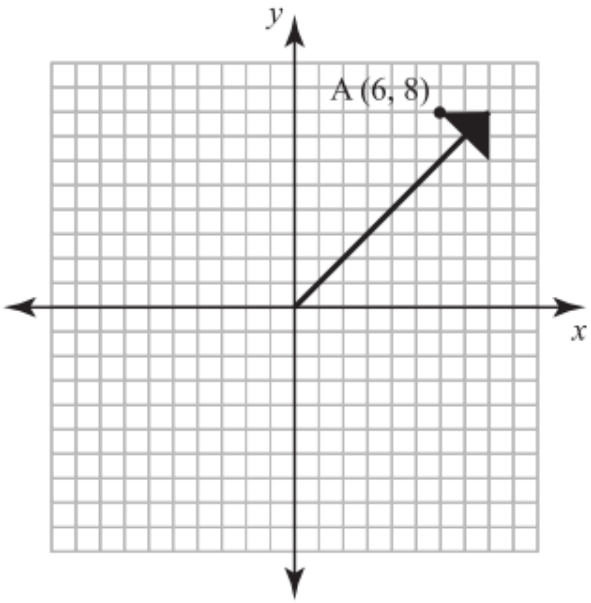

The arrow above represents the needle on a compass. The needle is rotated 180° in the clockwise direction. What are the coordinates of point A after the rotation?

A. $(-8, -6)$
B. $(-8, 6)$
C. $(-6, -8)$
D. $(6, -8)$

MA.912.G.7.7

29.

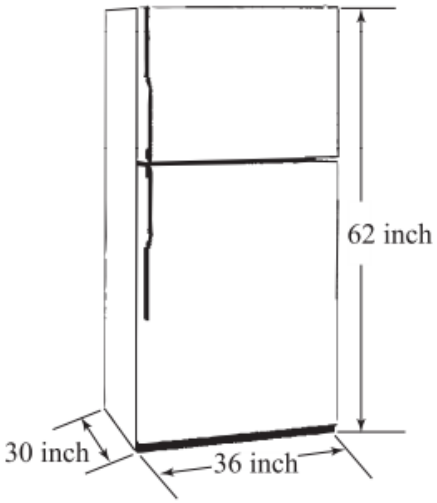

Frances bought a new refrigerator to replace her old refrigerator shown above. Her new refrigerator has the same length and width as the old refrigerator, but is 8 inches higher. How many more cubic inches of space are in Frances's new refrigerator compared to her old refrigerator?

Frances' Old Refrigerator

(Not drawn to scale.)

A. 8,640
B. 14,880
C. 17,856
D. 25,440

MA.912.G.7.5

30. A cereal box is 10.4 inches high, 7.4 inches long, and 2.3 inches wide. What is the volume of the cereal box rounded to the nearest cubic inch?

A. 77
B. 140
C. 177
D. 236

MA.912.G.4.7

31. John measured the sides of four triangles. He measured the side lengths of one triangle incorrectly. Which triangle was measured incorrectly?

A. ΔA, with sides measuring 6, 6, and 15
B. ΔB, with sides measuring 8, 9, and 10
C. ΔC, with sides measuring 1, 18, and 18
D. ΔD, with sides measuring 11, 15, and 24

MA.912.G.8.4

32.

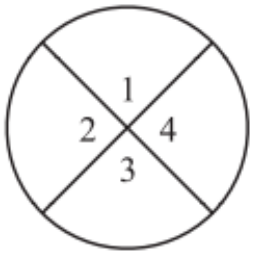

Mari created the circular window represented below. She knew that $\angle 1$ and $\angle 2$ were supplementary and that $\angle 1 \cong \angle 3$ because they were vertical angles. What must be true about $\angle 2$ and $\angle 3$?

(Not drawn to scale.)

A. $\angle 2 \cong \angle 3$
B. $\angle 2$ is complementary to $\angle 3$
C. $\angle 2$ is supplementary to $\angle 3$
D. $\angle 2$ and $\angle 3$ are both right angles

MA.912.G.7.5

33.

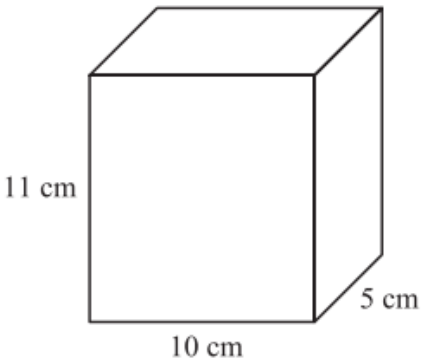

A company is planning to sell juice in boxes represented by the figure shown below. What is the total surface area of the box?

(Not drawn to scale.)

A. $330\ cm^2$
B. $380\ cm^2$
C. $430\ cm^2$
D. $550\ cm^2$

MA.912.G.6.6

34. The equation of a circle is $(x + 2)^2 + (y + 3)^2 = 4$. Which represents this equation?

A.

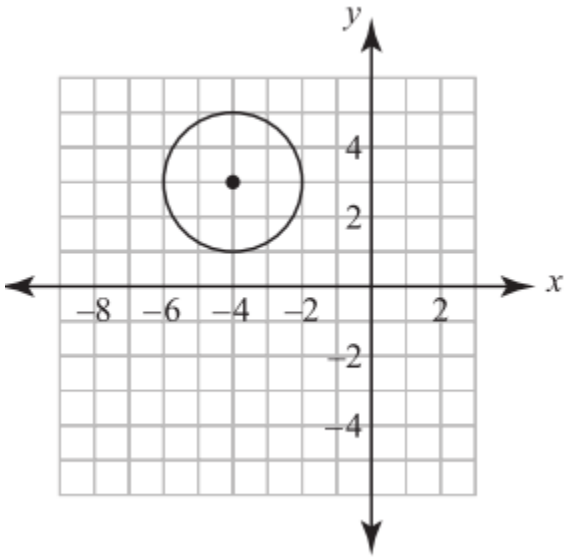

B.

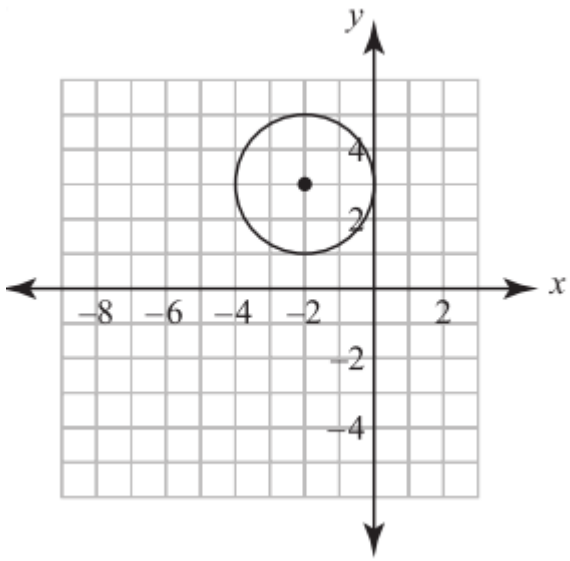

C.

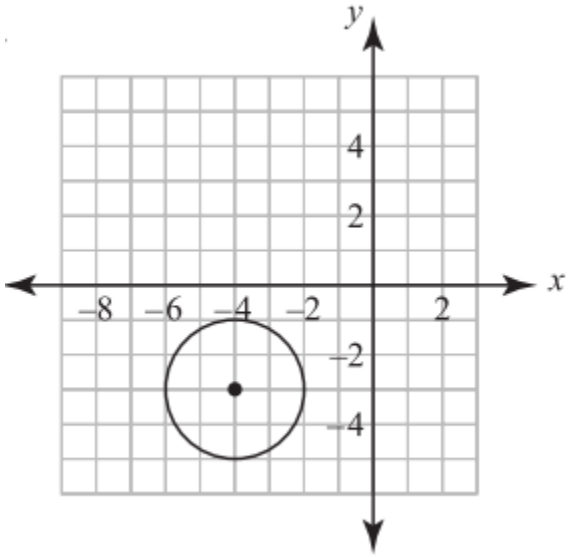

D.

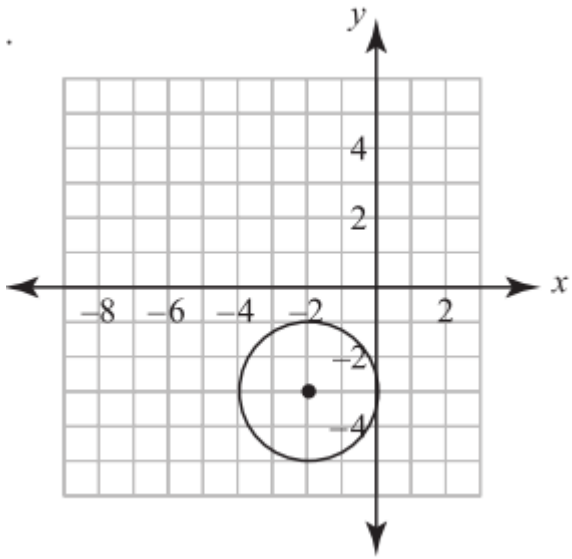

MA.912.G.2.2

35. Joe's garden is the shape of a hexagon. The measures of 5 of the angles are: 160°, 90°, 60°, 160°, and 80°. What is the measure of the remaining angle?

A. 110°
B. 120°
C. 160°
D. 170°

MA.912.G.2.5

36.

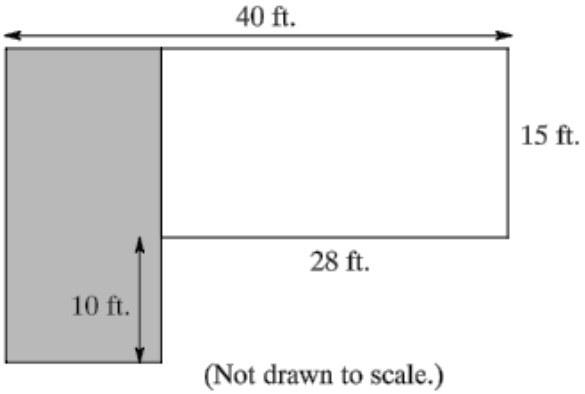

Shawn has a greenhouse in the shape shown in the figure below. He keeps new plants in the room represented by the shaded area. What is the perimeter of the room that is shaded?

A. 74 ft.
B. 86 ft.
C. 93 ft.
D. 130 ft.

MA.912.G.6.5

37.

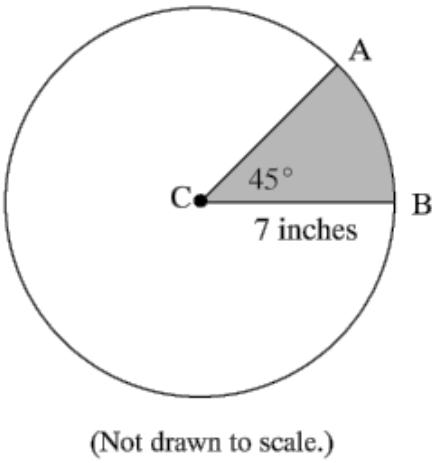

Themeasure of $\angle ACB\ is\ 45°$. The length $\overline{BC}$ is 7 inches. What is the area of sector ACB rounded to the nearest tenth?

A. $19.23\ in^2$
B. $45.0\ in^2$
C. $153.9\ in^2$
D. $315.0\ in^2$

MA.912.G.7.1

38.

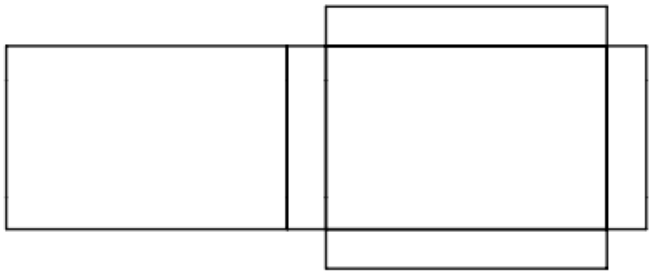

Which 3-dimensional shape can be formed from the net below?

A. Cube
B. Pyramid
C. Prism
D. Cylinder

MA.912.G.3.4

39.

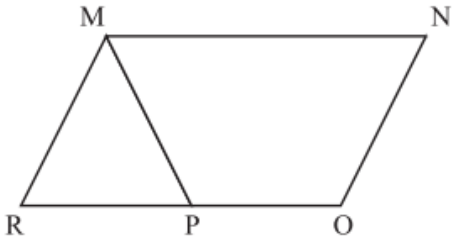

Figure $MNOP$ is an isosceles trapezoid, and figure $MNOR$ is a parallelogram.

If $m\angle MPR = 62$ degrees, what is $m\angle RMP$?

A. $56°$
B. $62°$
C. $118°$
D. $136°$

MA.912.G.5.4

40.

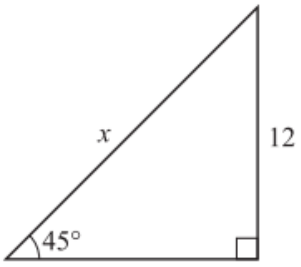

What is the value of x for the triangle below?

A. $\sqrt{2}$
B. $12\sqrt{2}$
C. $12\sqrt{3}$
D. 24

MA.912.G.2.3

41.

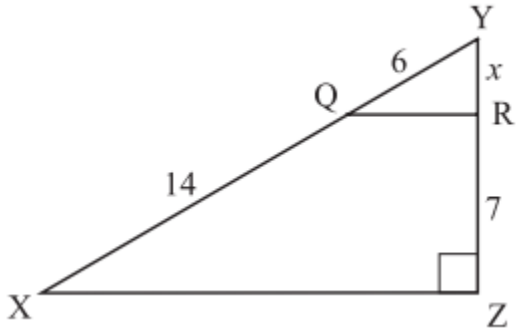

For ΔXYZ, $\overline{QR} \parallel \overline{XZ}$.

What is the length of $\overline{RY}$?

A. 3
B. 12
C. 13
D. 16

MA.912.T.2.1

42.

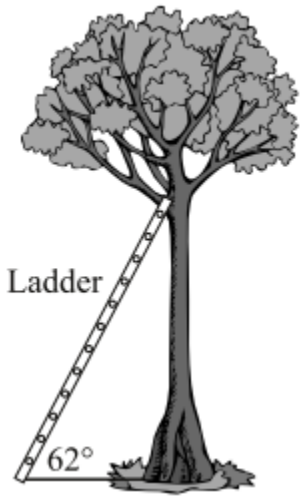

A cat is stuck in a tree. A firefighter's 15-foot ladder is leaning against the tree. The ladder and the ground form a $62°$ angle. How high above the ground does the ladder touch the tree?

A. $7.04\ ft.$
B. $13.24\ ft.$
C. $16.99\ ft.$
D. $28.21\ ft.$

MA.912.G.7.5

43.

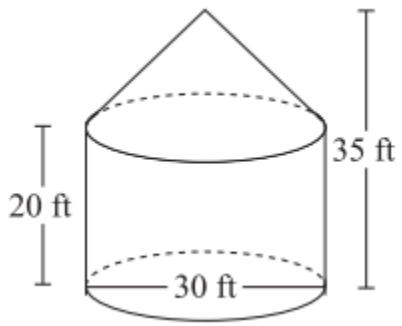

The grain bin below is made up of a cylinder with a cone on top.

To the nearest cubic foot, how much grain will this bin hold? Use $\pi = 3.14$.

A. $5{,}625\ cubic\ feet$
B. $17{,}663\ cubic\ feet$
C. $32{,}987\ cubic\ feet$
D. $70{,}650\ cubic\ feet$

MA.912.G.3.4

44. Hannah cut a quadrilateral from a piece of cardboard with the diagonals having the following characteristics.

- congruent
- perpendicular
- bisect each other

Which type of quadrilateral must Hannah have cut out?

A. parallelogram
B. rectangle
C. rhombus
D. square

MA.912.D.6.2

45. What is the contrapositive of the statement below?
If a triangle is isosceles, then it has two congruent sides.

A. If a triangle does not have two congruent sides, then it is not isosceles.
B. If a triangle is isosceles, then it does not have two congruent sides.
C. If a triangle has two congruent sides, then it is isosceles.
D. If a triangle is not isosceles, then it does not have two congruent sides.

MA.912.T.2.1

46.

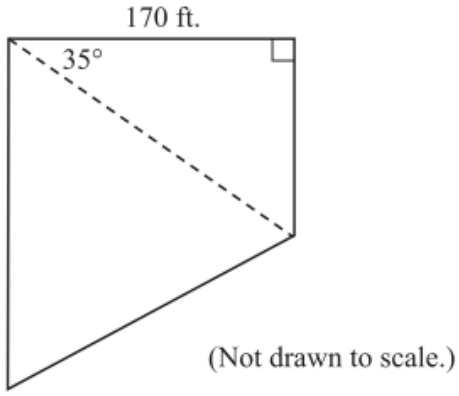

The lot of a building supply store is in the shape of a trapezoid as shown below. The broken line represents a fence used to divide the lot into two parts. What is the length to the nearest whole foot of the fence that divides the lot?

Building Supply Store Lot

A. $139\ ft.$
B. $208\ ft.$
C. $243\ ft.$
D. $296\ ft.$

MA.912.G.3.4

47.

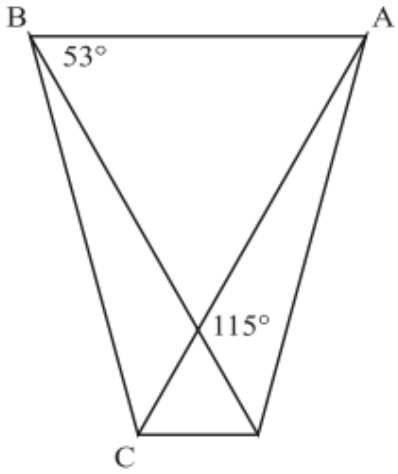

Using the figure below, what is the measurement of $\angle BAC$?

(Not drawn to scale.)

A. $37°$
B. $53°$
C. $62°$
D. $65°$

MA.912.G.6.5

48.

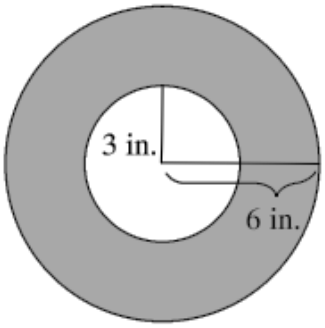

An insulated foam sleeve is made to fit over water pipe. The distance from the center of the water pipe to the edge of the sleeve is $6\ inches$. The hole in the center has a radius of $3\ inches$. What is the area of the face of the foam sleeve? Use $\pi = 3.14$.

(Not drawn to scale.)

A. $9.42\ in^2$
B. $18.84\ in^2$
C. $84.78\ in^2$
D. $141.30\ in^2$

MA.912.G.7.1

49.

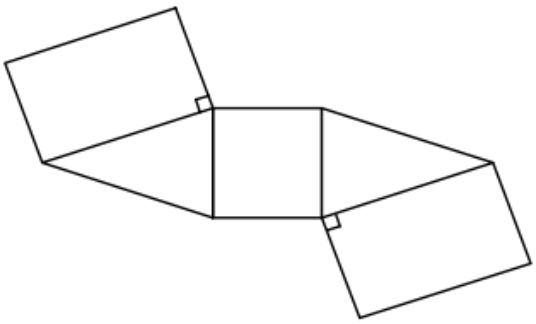

The net in the figure below can be folded into which of the following three-dimensional solids?

A. Triangular prism
B. Rectangular prism
C. Triangular pyramid
D. Square pyramid

MA.912.G.7.1

50. Two tetrahedra are congruent. One tetrahedron is glued to the other so that the glued faces of the two tetrahedra completely cover each other, producing a new polyhedron. How many faces does the new polyhedron have?

A. 6
B. 7
C. 8
D. 9

MA.912.G.3.4

51.

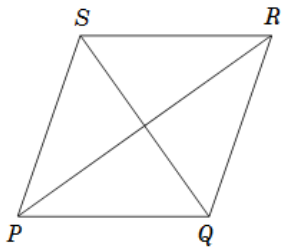

If $PQRS$ is a rhombus, which statement must be true?

A. $\angle PSR$ is a right angle.
B. $\overline{PR} \cong \overline{QS}$
C. $\angle PQR \cong \angle QRS$
D. $\overline{PQ} \cong \overline{QR}$

MA.912.G.2.2

52. The measure of each exterior angle of a regular polygon is $45°$. How many sides does the polygon have?

A. 4
B. 5
C. 8
D. 9

MA.912.G.8.4

53.

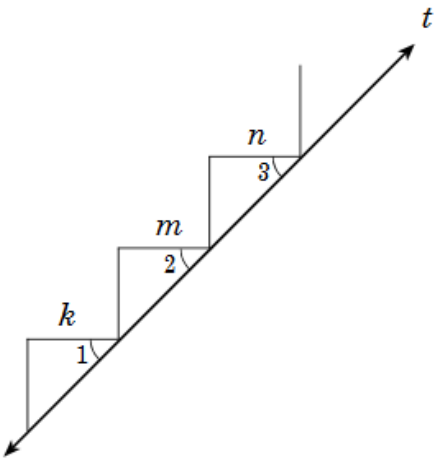

Given: $k \parallel m \parallel n$

Which statement justifies the conclusion that $\angle 1 \cong \angle 2 \cong \angle 3$

A. If $k \parallel m \parallel n$ and are cut by transversal t, then alternate interior angles are congruent.
B. If $k \parallel m \parallel n$ and are cut by transversal t, then vertical angles are congruent.
C. If $k \parallel m \parallel n$ and are cut by transversal t, then alternate exterior angles are congruent.
D. If $k \parallel m \parallel n$ and are cut by transversal t, then corresponding angles are congruent.

MA.912.D.6.2

54. Which statement is the inverse of the statement below?
If a quadrilateral is a rectangle, then it is a parallelogram.

A. If a quadrilateral is not a parallelogram, then it is not a rectangle.
B. If a quadrilateral is a parallelogram, then it is a rectangle.
C. If a quadrilateral is not a rectangle, then it is not a parallelogram.
D. A quadrilateral is a rectangle if and only if it is a parallelogram.

MA.912.G.2.3

55.

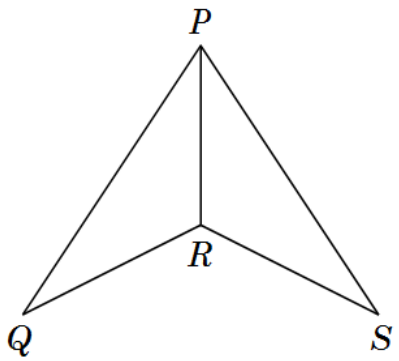

Which parts must be congruent to prove $\Delta PQR \cong \Delta PSR$ by SAS?

A. $\angle Q \cong \angle S$ and $\overline{QP} \cong \overline{SP}$
B. $\angle Q \cong \angle S$ and $\overline{QR} \cong \overline{SR}$
C. $\angle QRP \cong \angle SRP$ and $\overline{QP} \cong \overline{SP}$
D. $\angle QPR \cong \angle SPR$ and $\overline{QP} \cong \overline{SP}$

MA.912.G.7.1

56.

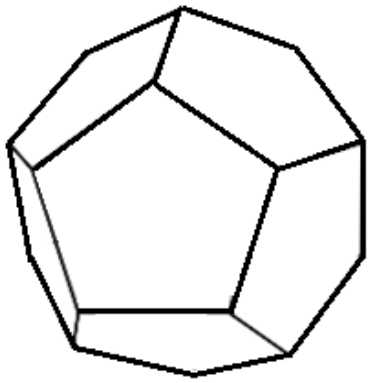

The igure below is a dodecahedron, one of the Platonic Solids.

How many edges does this solid have?

A. 40
B. 30
C. 20
D. 10

MA.912.G.4.6

57.

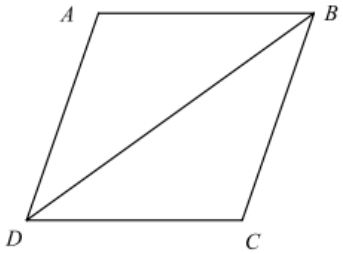

What is the missing reason for the proof?

Given: Parallelogram ABCD with diagonal BD

Prove: $\Delta ABD \cong \Delta CDB$

Statements	Reasons
1. $\overline{AD} \parallel \overline{BC}$	1. Definition of parallelogram
2. $\angle ADB \cong \angle CBD$	2. Alternate Interior Angles Theorem
3. $\overline{AB} \parallel \overline{CD}$	3. Definition of parallelogram
4. $\angle ABD \cong \angle CDB$	4. Alternate Interior Angles Theorem
5. $\overline{DB} \cong \overline{DB}$	5. Reflexive Property of Congruence
6. $\Delta ABD \cong \Delta CDB$	6. ?

A. Reflexive Property of Congruence
B. ASA
C. Alternate Interior Angles Theorem
D. SSS

MA.912.G.5.4

58.

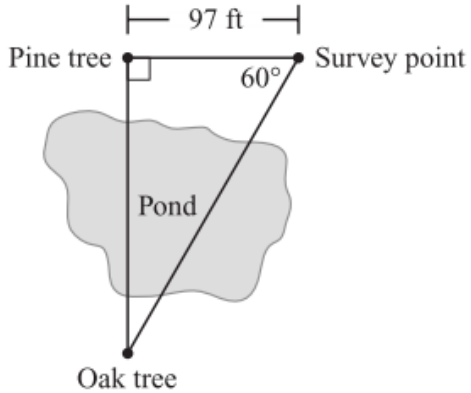

As an assignment, two students in a surveying class had to ind the distance between two trees separated by a pond. Starting at the pine tree, they walked until they found a point that they marked as the survey point. The angle formed between the pine tree, the survey point, and the oak tree was 60°. Their sketch is shown below.

To the nearest foot, what is the distance between the pine tree and the oak tree?

A. $168\ ft.$
B. $194\ ft.$
C. $291\ ft.$
D. $336\ ft.$

MA.912.D.6.2

59. Look at the conditional statement.

"If a figure is a pentagon, then it has five sides"

Which statement is the inverse?

A. If a figure has five sides, then it is a pentagon.
B. If a figure is a pentagon, then it does not have five sides.
C. If a figure does not have five sides, then it is not a pentagon.
D. If a figure is not a pentagon, then it does not have five sides.

MA.912.G.3.4

60.

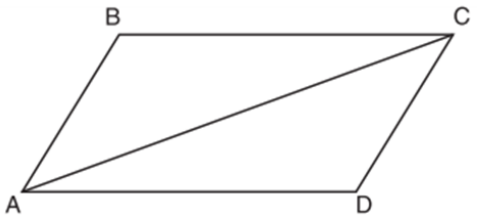

Given that ABCD is a parallelogram, a student wrote the proof below to show that a pair of its opposite angles are congruent.

Statement	Reason
1. ABCD is a parallelogram.	1. Given
2. $\overline{BC} \cong \overline{AD}$ $\overline{AB} \cong \overline{DC}$	2. Opposite sides of a parallelogram are congruent.
3. $\overline{AC} \cong \overline{CA}$	3. Reflexive Postulate of Congruency
4. $\triangle ABC \cong \triangle CDA$	4. Side-Side-Side
5. $\angle B \cong \angle D$	5. _____

What is the reason justifying that $\angle B \cong \angle D$?

A. Opposite angles in a quadrilateral are congruent.
B. Parallel lines have congruent corresponding angles.
C. Corresponding parts of congruent triangles are congruent.
D. Alternate interior angles in congruent triangles are congruent.

MA.912.G.2.2

61.

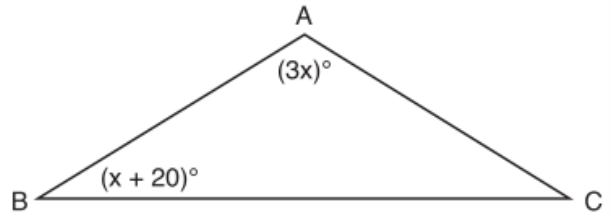

In the diagram below of ΔABC, $\overline{AB} \cong$, $\overline{AC}$, $m\angle A = 3x$, and $m\angle B = x + 20$.

What is the value of x?

A. 10
B. 28
C. 32
D. 40

MA.912.D.6.2

62. What is the converse of the statement ***"If Bob does his homework, then George gets candy"***?

A. If George gets candy, then Bob does his homework.
B. Bob does his homework if and only if George gets candy.
C. If George does not get candy, then Bob does not do his homework.
D. If Bob does not do his homework, then George does not get candy.

MA.912.G.4.7

63. In $\triangle PQR$, $PQ = 8$, $QR = 12$, and $RP = 13$. Which statement about the angles of $\triangle PQR$ must be true?

A. $m\angle Q > m\angle P > m\angle R$
B. $m\angle R > m\angle P > m\angle Q$
C. $m\angle Q > m\angle R > m\angle P$
D. $m\angle P > m\angle R > m\angle Q$

MA.912.D.6.2

64. What is the contrapositive of the statement, ***"If I am tall, then I will bump my head"***?

A. If I bump my head, then I am tall.
B. If I do not bump my head, then I am tall.
C. If I am tall, then I will not bump my head.
D. If I do not bump my head, then I am not tall.

MA.912.G.2.3

65.

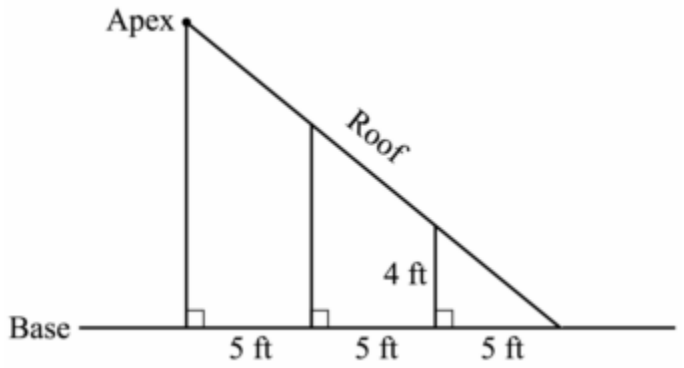

The diagram below shows a part of a roof. The highest part of the roof is called the apex.

How many feet above the base is the apex of the roof?

A. 8
B. 9
C. 12
D. 20

MA.912.G.2.3

66.

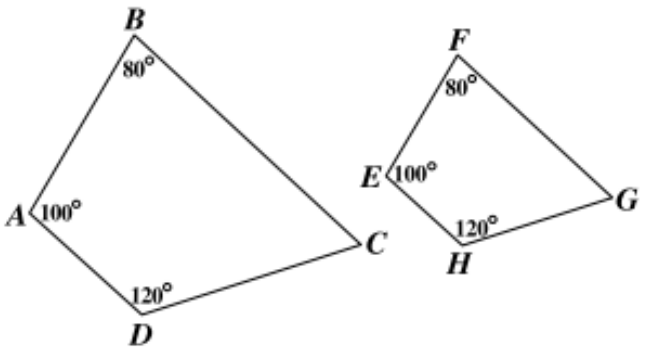

In the diagram below, ABCD is similar to $EFGH$.

If $\frac{AB}{EF} = \frac{3}{2}$ and the perimeter of $ABCD$ is 12, what is the perimeter of $EFGH$?

A. 27
B. 18
C. 15
D. 8

MA.912.G.1.3

67.

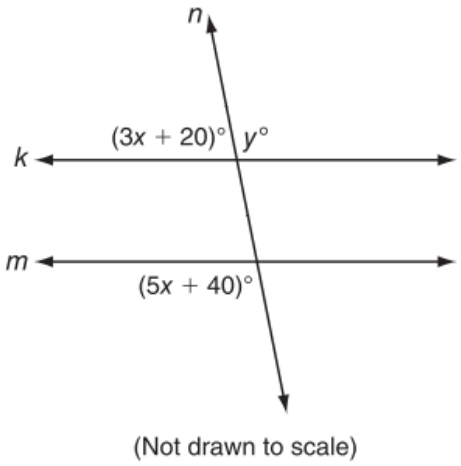

In the figure below, $k \parallel m$.

What is the value of y ?

A. $y = 15$
B. $y = 70$
C. $y = 115$
D. $y = 120$

MA.912.G.4.6

68.

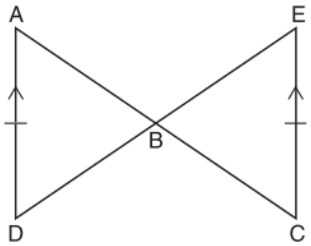

Given: $\overline{AD} \parallel \overline{EC}$, and $\overline{AD} \cong \overline{EC}$

Prove: $AB \cong CB$

Shown below are the statements and reasons for the proof. They are not in the correct order.

Statement	Reason
I. $\triangle ABD \cong \triangle CBE$	I. AAS
II. $\angle ABD \cong \angle EBC$	II. Vertical angles are congruent.
III. $\overline{AD} \parallel \overline{EC}$, $\overline{AD} \cong \overline{EC}$	III. Given
IV. $\overline{AB} \cong \overline{CB}$	IV. Corresponding parts of congruent triangles are congruent.
V. $\angle DAB \cong \angle ECB$	V. If two parallel lines are cut by a transversal, the alternate interior angles are congruent.

Which of these is the most logical order for the statements and reasons?

A. I, II, III, IV, V
B. III, II, V, I, IV
C. III, II, V, IV, I
D. II, V, III, IV, I

MA.912.T.2.1

69.

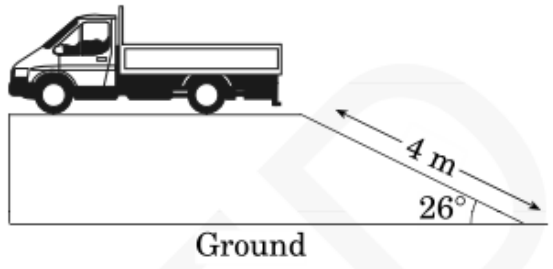

A truck is at the top of a ramp as shown below.

Approximately how high above the ground is the truck?

A. 4.45 m
B. 3.59 m
C. 1.95 m
D. 1.75 m

MA.912.G.7.7

70. If a cube with side length 6 inches has its dimensions divided in half, what will be the volume of the new cube?

A. 108 cubic inches
B. 54 cubic inches
C. 27 cubic inches
D. 9 cubic inches

MA.912.G.2.5

71.

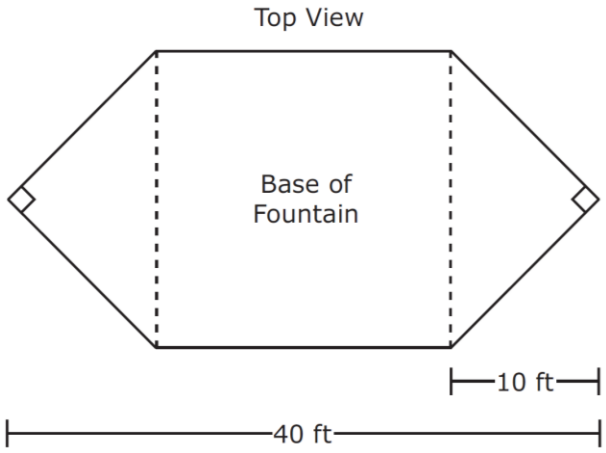

When viewed from above, the base of a water fountain has the shape of a hexagon composed of a square and 2 congruent isosceles right triangles, as represented in the diagram below.

Which of the following measurements best represents the perimeter of the water fountain's base in feet?

A. $(20 + 20\sqrt{2})$ft
B. $(20 + 40\sqrt{2})$ft
C. $(40 + 20\sqrt{2})$ft
D. $(40 + 40\sqrt{2})$ft

MA.912.G.5.4

72.

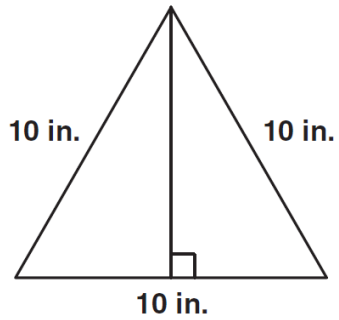

What is the area, in square inches, of the triangle below?

A. 25
B. $25\sqrt{3}$
C. 50
D. $50\sqrt{3}$

MA.912.G.8.4

73.

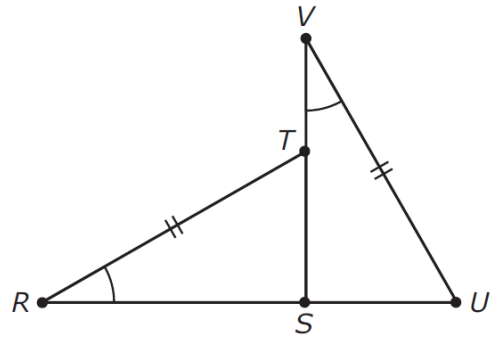

Triangles $\overline{RST}$ and $\overline{VSU}$ are shown below.

Given: $\angle R \cong \angle V$

$\overline{RT} \cong \overline{VU}$

Which additional condition is sufficient to prove that $\overline{RS} \cong \overline{SV}$?

A. $\overline{TS} \cong \overline{SU}$
B. $\overline{VS} \perp \overline{RU}$
C. $\overline{RS} \cong \overline{SU}$
D. $\angle VUS \cong \angle RST$

MA.912.G.4.6

74.

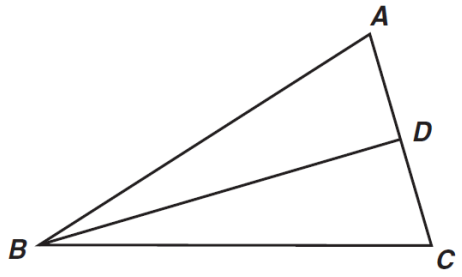

Use the proof to answer the question below.

Given: $\overline{AB} \cong \overline{BC}$; D is the midpoint of $\overline{AC}$

Prove: $\Delta ABD \cong \Delta CBD$

	Statement		Reason
1.	$\overline{AB} \cong \overline{BC}$; D is the midpoint of $\overline{AC}$	1.	Given
2.	$\overline{AD} \cong \overline{CD}$	2.	Definition of Midpoint
3.	$\overline{BD} \cong \overline{BD}$	3.	Reflexive Property
4.	$\triangle ABD \cong \triangle CBD$	4.	?

What reason can be used to prove that the triangles are congruent?

A. AAS
B. ASA
C. SAS
D. SSS

MA.912.G.8.4

75.

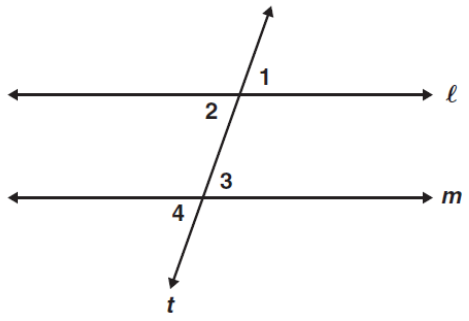

Given: $\angle 2 \cong \angle 3$
Prove: $\angle 1 \cong \angle 4$

Statement	Reason
1. $\angle 2 \cong \angle 3$	1. Given
2. $\angle 1 \cong \angle 2; \angle 3 \cong \angle 4$	2. ?
3. $\angle 1 \cong \angle 4$	3. Transitive Property

What reason can be used to justify statement 2?

A. Complements of congruent angles are congruent.
B. Vertical angles are congruent.
C. Supplements of congruent angles are congruent.
D. Corresponding angles are congruent.

MA.912.G.7.5

76.

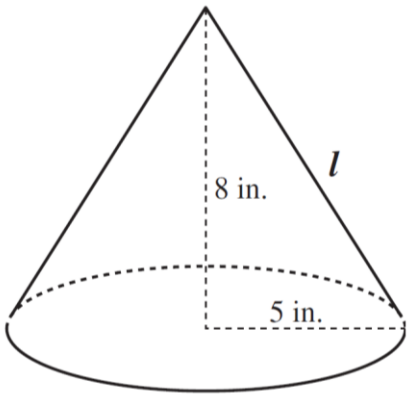

A right circular cone has radius 5 inches and height 8 inches. What is the lateral area of the cone?

A. 40π sq. in
B. 445π sq. in
C. $5\pi\sqrt{39}$ sq. in
D. $5\pi\sqrt{89}$ sq. in

MA.912.G.5.4

77.

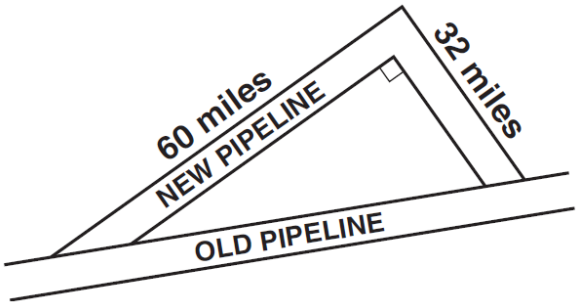

A new pipeline is being constructed to re-route its oil flow around the exterior of a national wildlife preserve. The plan showing the old pipeline and the new route is shown below.

About how many extra miles will the oil flow once the new route is established?

A. 24
B. 68
C. 92
D. 160

MA.912.G.6.6

78. The point $(-3, 2)$ lies on a circle whose equation is $(x+3)^2 + (y+1)^2 = r^2$. Which of the following must be the radius of the circle?

A. 3
B. $\sqrt{10}$
C. 9
D. 10

MA.912.T.2.1

79.

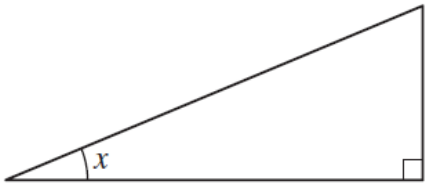

In the figure below, if $\sin x = \frac{5}{13}$, what are $\cos x$ and $\tan x$?

A. $\cos x = \frac{12}{13}$ *and* $\tan x = \frac{5}{12}$
B. $\cos x = \frac{12}{13}$ *and* $\tan x = \frac{12}{5}$
C. $\cos x = \frac{13}{12}$ *and* $\tan x = \frac{5}{12}$
D. $\cos x = \frac{13}{12}$ *and* $\tan x = \frac{13}{5}$

MA.912.G.2.4

80.

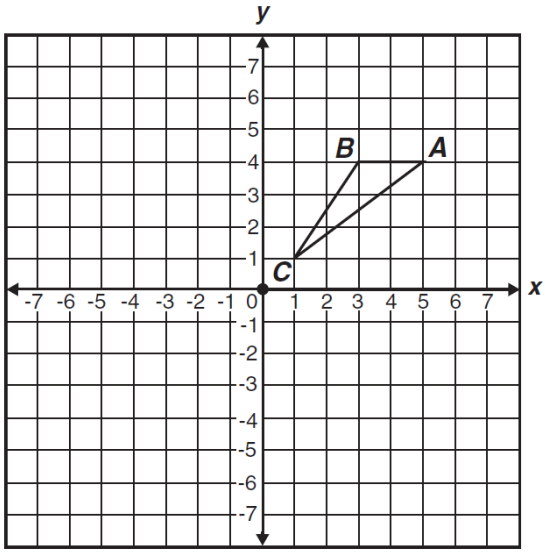

If triangle ABC is rotated 180 degrees about the origin, what are the coordinates of A'?

A. $(-5, -4)$
B. $(-5, 4)$
C. $(-4, 5)$
D. $(-4, -5)$

MA.912.G.4.6

81.

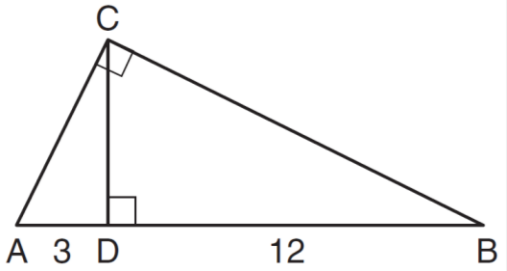

In the diagram below of right triangle ABC, altitude $\overline{CD}$ is drawn to hypotenuse $\overline{AB}$.

If $AD = 3$ and $DB = 12$, what is the length of altitude $\overline{CD}$?

A. $6\sqrt{5}$
B. 6
C. $3\sqrt{5}$
D. 3

MA.912.D.6.2

82. What is the converse of the following statement?
If Gerald goes swimming, then he will wear his red swimsuit.

A. If Gerald wears his red swimsuit, then he will go swimming.
B. If Gerald does not go swimming, then he will not wear his red swimsuit.
C. If Gerald does not wear his red swimsuit, then he will not go swimming.
D. If Gerald goes swimming, then he will wear his blue swimsuit.

MA.912.G.6.5

83. A sector of a circle is created from a central angle with a measure of 60°. If the diameter of the circle is 6 inches, what is the area of the sector?

A. $8\pi\ in^2$
B. $6\pi\ in^2$
C. $2\pi\ in^2$
D. $1.5\pi\ in^2$

MA.912.G.7.1

84.

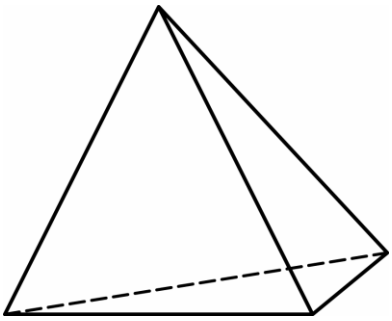

The figure below represents a solid. For this solid, what are E, the number of edges, and F, the number of faces?

A. E = 6, F = 4
B. E = 6, F = 3
C. E = 4, F = 6
D. E = 3, F = 5

MA.912.G.8.4

85. Given: $\overleftrightarrow{XY}$ and $\overleftrightarrow{ZW}$ intersect at point A.
Which conjecture is always true about the given statement?

A. XA = AY
B. $\angle XAZ$ is acute
C. $\overleftrightarrow{XY}$ is perpendicular to $\overleftrightarrow{ZW}$
D. X, Y, Z, and W are noncollinear

MA.912.G.7.5

86. A right triangular pyramid has a height of 10 inches and a base area of 41.57 square inches. What is the volume, in cubic inches, of the pyramid?

A. 138.56
B. 207.85
C. 277.13
D. 415.69

MA.912.G.7.1

87. When folded on the dotted lines, which net will not form a rectangular prism?

A.

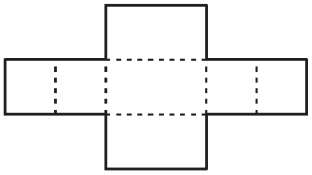

B.

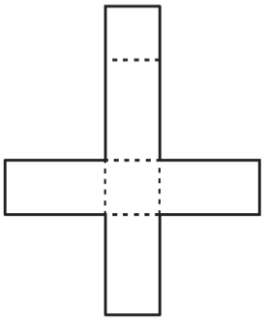

C.

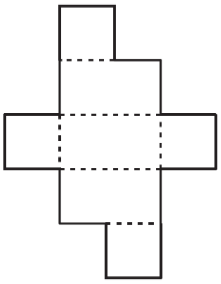

D.

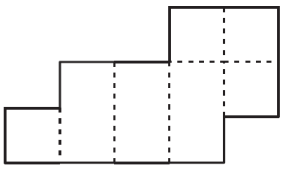

MA.912.G.7.1

88. How many faces, edges, and vertices does a square pyramid have?
    A. 4 faces, 6 edges, and 4 vertices
    B. 5 faces, 6 edges, and 6 vertices
    C. 5 faces, 8 edges, and 5 vertices
    D. 6 faces, 12 edges, and 8 vertices

MA.912.T.2.1

89.

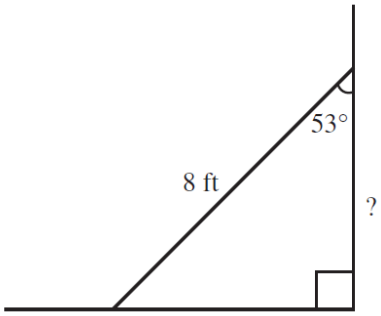

The diagram shows an 8-foot ladder leaning against a wall. The ladder makes a 53angle with the wall. Which is closest to the distance up the wall the ladder reaches?

    A. 3.2 ft.
    B. 4.8 ft.
    C. 6.4 ft.
    D. 9.6 ft.

MA.912.G.7.1

90.

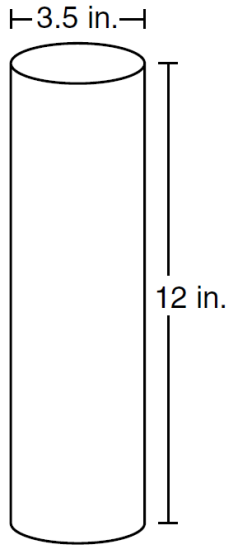

The owners of Neatly Packaged Company make a cylindrical container that has the dimensions shown below.

What is the approximate lateral surface area available for the package label?

A. 131.95 in^2
B. 151.19 in^2
C. 263.89 in^2
D. 115.45 in^2

MA.912.G.7.1

91.

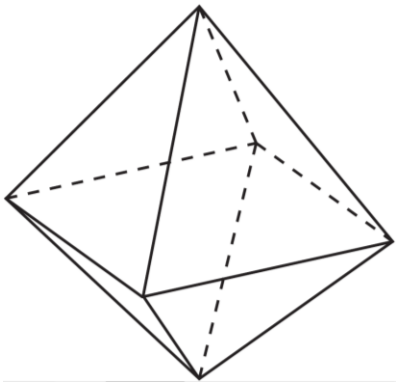

How many vertices does the polyhedron below have?

A. 3
B. 5
C. 6
D. 8

MA.912.G.4.6

92.

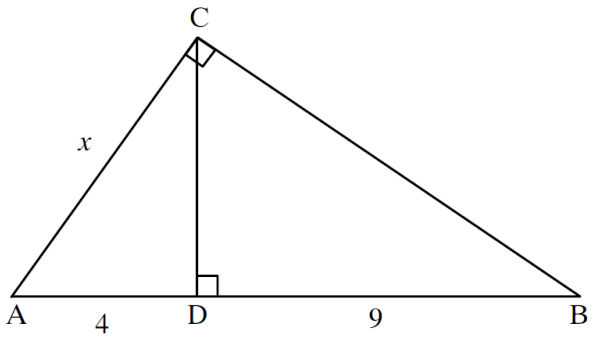

CD is the altitude to the hypotenuse of ΔABC. What is AC?

A. 6
B. $5\sqrt{2}$
C. $2\sqrt{13}$
D. $7\frac{1}{2}$

MA.912.T.2.1

93.

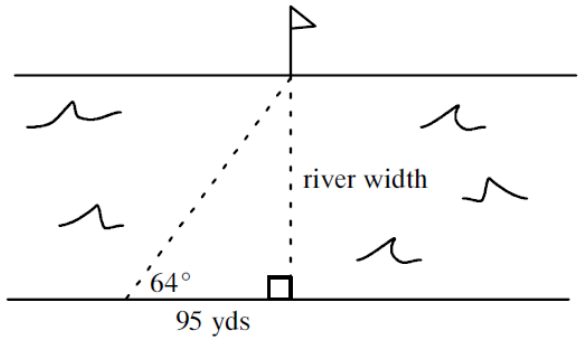

A surveyor needs to find the width of the Miami River. Sighting a flagpole on the riverbank, the surveyor walks 95 yards along the riverbank. If the line of sight to the flagpole is 64°, what is the width of the river? Round to the nearest whole yard.

(Not drawn to scale.)

A. 42 yards
B. 46 yards
C. 85 yards
D. 195 yards

MA.912.G.7.5

94. A box of tissues measures 4.5 inches wide, 4 inches high, and 9.5 inches long. What is the surface area of the box to the nearest square inch?

A. 99
B. 171
C. 198
D. 342

MA.912.T.2.1

95.

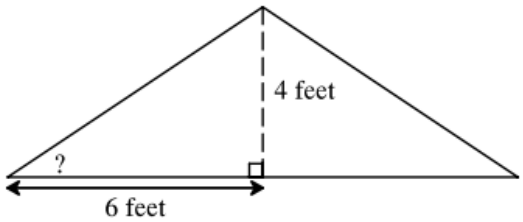

A roof rises 4 feet over a horizontal distance of 6 feet. What is the approximate angle formed by the horizontal and the roof?

(Not drawn to scale.)

A. $34°$
B. $42°$
C. $48°$
D. $88°$

MA.912.G.3.4

96.

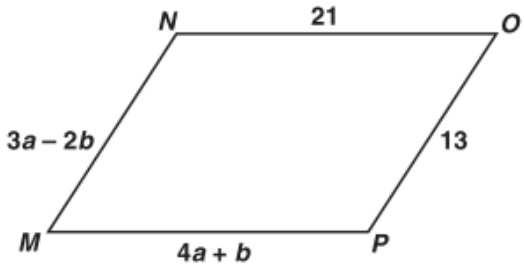

What values of a and b make quadrilateral $MNOP$ a parallelogram?

A. a= 1, b= 5
B. a = 5, b = 1
C. a = $\frac{11}{7}$, b = $\frac{34}{7}$
D. a = $\frac{34}{7}$, b = $\frac{11}{7}$

MA.912.G.5.4

97.

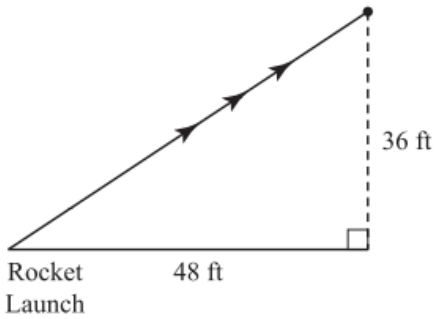

A model rocket is launched. It rises to a point 36 feet above the ground, and is 48 feet along the ground from the lift-off site, as shown below. What is the length of the rocket's path in the air, to the nearest foot?

MA.912.G.6.5

98.

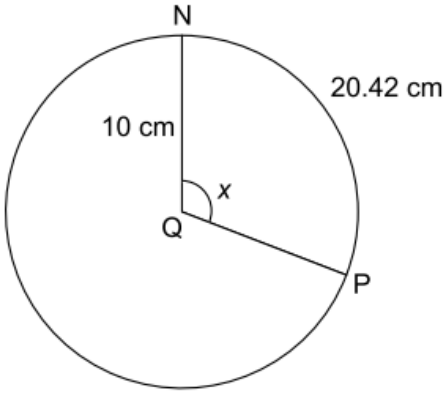

This circle, with center point Q, has a radius of 10 centimeters. The length of the minor arc NP is 20.42 centimeters. To the nearest degree, what is the value of x?

A. 110º
B. 117º
C. 204º
D. 233º

MA.912.G.3.4

99.

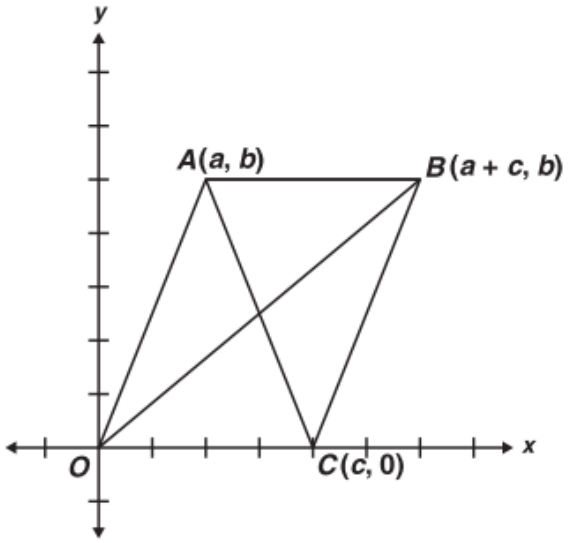

Figure $ABCO$ is a parallelogram.

What are the coordinates of the point of intersection of the diagonals?

A. $\left(\frac{a}{2}, \frac{b}{2}\right)$
B. $\left(\frac{c}{2}, \frac{b}{2}\right)$
C. $\left(\frac{a}{2}, \frac{b}{2}\right)$
D. $\left(\frac{a+c}{2}, \frac{b}{2}\right)$

MA.912.G.2.4

100.

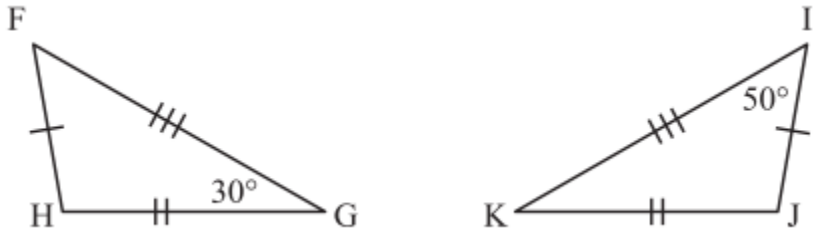

In the figure below, $\Delta FGH \cong \Delta IKJ$.

What is the measure of $\angle IJK$?

A. $10°$
B. $30°$
C. $100°$
D. $130°$

MA.912.G.1.1

101.

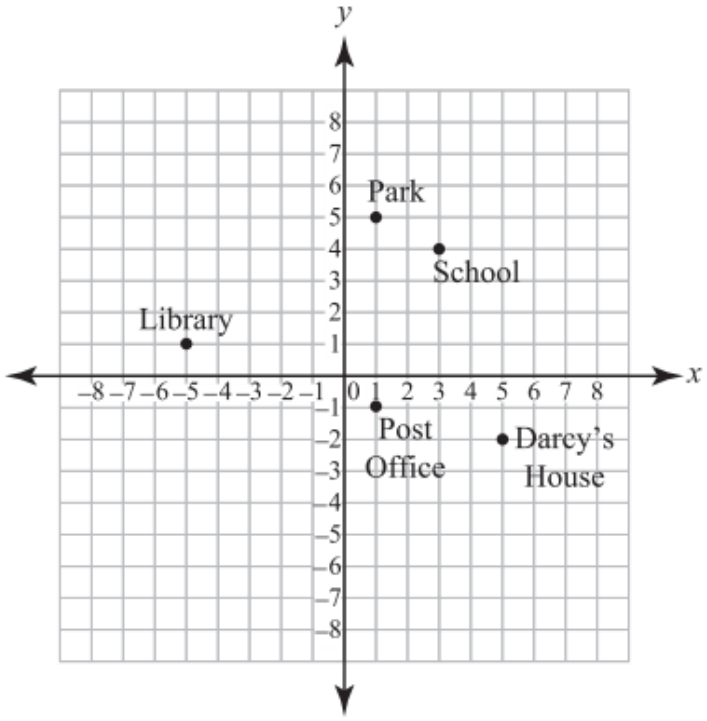

Darcy used a coordinate grid, shown below, to sketch the locations of some important buildings in her town. Each block represents 1 square mile.

If Darcy could travel in a straight line from her house to school, how many miles would she travel?

A. 5.1 miles
B. 6.3 miles
C. 8.2 miles
D. 9.1 niles

MA.912.G.6.5

102.

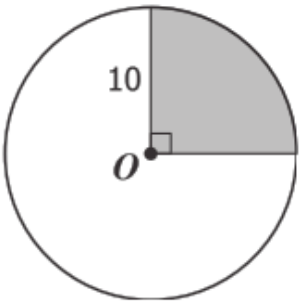

Find the area of the shaded sector of circle O.

A. 5π
B. 20π
C. 25π
D. 50π

MA.912.G.6.6

103.

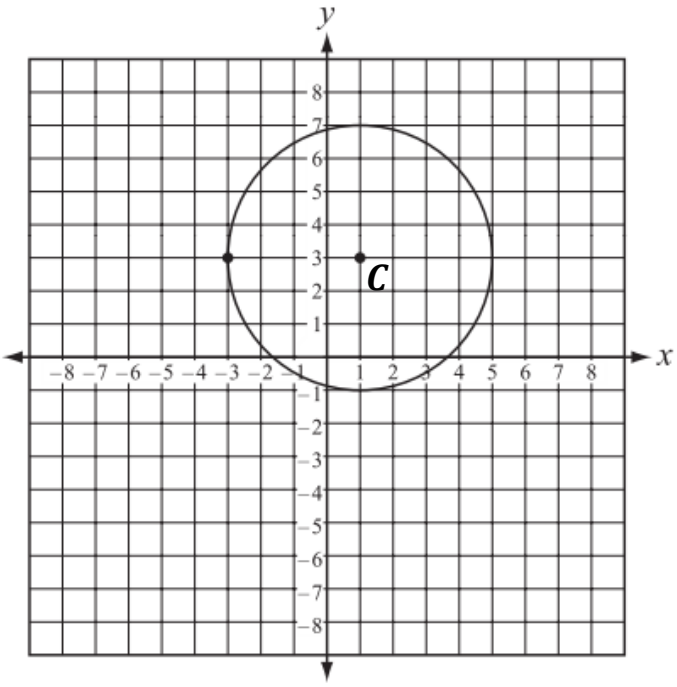

A factory uses the pattern shown below to cut circles out of sheet metal to make the bottoms of buckets.

If the center of the circle is $\boldsymbol{C}$, what is the equation of the edge of the circular pattern?

A. $(x-1)^2 + (y-3)^2 = 16$
B. $(x-1)^2 + (y-3)^2 = 25$
C. $(x-3)^2 + (y-1)^2 = 16$
D. $(x-3)^2 + (y-1)^2 = 25$

MA.912.T.2.1

104.

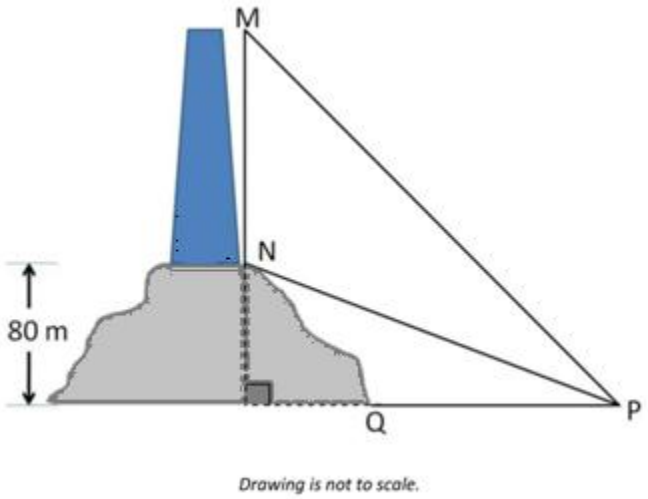

A lighthouse stands on a hill 80 meters above sea level. The measure of $\angle MPQ$ is 60°and the measure of $\angle NPQ$ is 30°.

What is the height of the lighthouse?

A. 80 meters
B. 120 meters
C. 160 meters
D. 240 meters

MA.912.G.7.1

105.

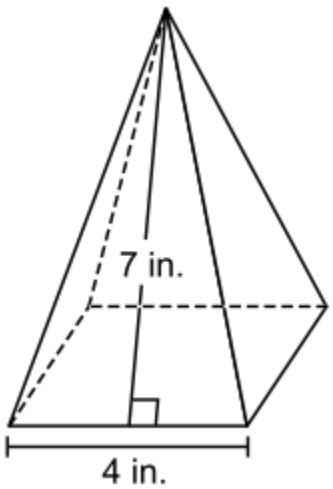

This right square pyramid has a base length of 4 inches and a slant height of 7 inches. What is the surface area of the pyramid?

A. 28 square inches
B. 44 square inches
C. 56 square inches
D. 72 square inches

1	MA.912.G.1.1	D
2	MA.912.G.1.1	4
3	MA.912.G.1.3	A
4	MA.912.G.2.2	B
5	MA.912.G.6.6	D
5	MA.912.G.7.5	C
7	MA.912.G.3.3	A
8	MA.912.G.2.4	C
9	MA.912.T.2.1	A
10	MA.912.T.2.1	C
11	MA.912.G.2.5	B
12	MA.912.D.6.2	A
13	MA.912.G.6.5	B
14	MA.912.G.1.3	D
15	MA.912.G.3.4	C
16	MA.912.G.2.3	B
17	MA.912.G.3.2	C
18	MA.912.G.2.3	C
19	MA.912.G.7.7	C
20	MA.912.G.5.4	A
21	MA.912.G.7.7	C
22	MA.912.G.5.4	D
23	MA.912.G.2.4	C
24	MA.912.G.1.3	C
25	MA.912.G.3.4	C
26	MA.912.G.2.5	D
27	MA.912.G.2.5	C
28	MA.912.G.2.4	C
29	MA.912.G.7.7	A
30	MA.912.G.7.5	C
31	MA.912.G.4.7	A
32	MA.912.G.8.4	C
33	MA.912.G.7.5	C
34	MA.912.G.6.6	D
35	MA.912.G.2.2	D
36	MA.912.G.2.5	A
37	MA.912.G.6.5	A
38	MA.912.G.7.1	C
39	MA.912.G.3.4	A
40	MA.912.G.5.4	B
41	MA.912.G.2.3	A
42	MA.912.T.2.1	B
43	MA.912.G.7.5	B
44	MA.912.G.3.4	D
45	MA.912.D.6.2	A
46	MA.912.T.2.1	B
47	MA.912.G.3.4	C
48	MA.912.G.6.5	C
49	MA.912.G.7.1	A
50	MA.912.G.7.1	A

51	MA.912.G.3.4	D
52	MA.912.G.2.2	C
53	MA.912.G.8.4	D
54	MA.912.D.6.2	C
55	MA.912.G.2.3	D
56	MA.912.T.2.1	B
57	MA.912.G.4.6	B
58	MA.912.G.5.4	A
59	MA.912.D.6.2	D
60	MA.912.G.3.4	C
61	MA.912.G.2.2	B
62	MA.912.D.6.2	A
63	MA.912.G.4.7	A
64	MA.912.D.6.2	D
65	MA.912.G.2.3	C
66	MA.912.G.2.3	D
67	MA.912.G.1.3	C
68	MA.912.G.4.6	B
69	MA.912.T.2.1	D
70	MA.912.G.7.7	C
71	MA.912.G.2.5	D
72	MA.912.G.5.4	B
73	MA.912.G.8.4	B
74	MA.912.G.4.6	D
75	MA.912.G.8.4	B
76	MA.912.G.7.5	D
77	MA.912.G.5.4	A
78	MA.912.G.6.6	A
79	MA.912.T.2.1	A
80	MA.912.G.2.4	A
81	MA.912.G.4.6	B
82	MA.912.D.6.2	A
83	MA.912.G.6.5	D
84	MA.912.G.7.1	A
85	MA.912.G.8.4	D
86	MA.912.G.7.5	A
87	MA.912.G.7.1	D
88	MA.912.G.7.1	C
89	MA.912.T.2.1	B
90	MA.912.G.7.1	A
91	MA.912.G.7.1	C
92	MA.912.G.4.6	C
93	MA.912.T.2.1	D
94	MA.912.G.7.5	C
95	MA.912.T.2.1	A
96	MA.912.G.3.4	B
97	MA.912.G.5.4	60
98	MA.912.G.6.5	B
99	MA.912.G.3.4	D
100	MA.912.G.2.4	C

101	MA.912.G.1.1	B
102	MA.912.G.6.5	C
103	MA.912.G.6.6	A
104	MA.912.T.2.1	C
105	MA.912.G.7.1	D