Quilgo® Cognitive Aptitude Online Assessment

May 13th, 2024

rakhazaidi786@gmail.com

Score: 90/150 (60%)
Confidence: Low

Start: 22:10 +05:00
Duration: 15 minutes / 15 (In time)

Proctoring

Settings: Activity
Left test: 11
Patterns detected: 4 *(see answers below)*

Answers

Math & Logic

Number series, equation building, and quantitative relations.

James has *11kg* of oranges and he needs to store these oranges in *boxes*. Each *box* can hold up to *2kg*. **What is the minimum amount of boxes does James need?**

10 points

Answer: 6 boxes
Correct

The faucet capacity is *5 litres per minute*. **How much time will it take to fully fill a *900 litre* swimming pool?**

10 points

Answer: 3 hours
Correct

It takes *1* minute for Jessica to shred a *single* onion. **How many onions will Jessica fully shred in *100 seconds*?**

10 points

Answer: 1 onion
Correct

Kara's dog weights 6kg. Her cat weights by 1.5 times less than her dog. Each animal needs 10g of food per kg per day. **How much food does Kara need to give her pets every day?**

Answer: 140g
Incorrect
Correct answer: 100g

You throw 3 cubic dice that can draw numbers from 1 to 6. **What is the probability of drawing all three numbers *the same*?**

10 points

Answer: 1/36
Correct

Patterns detected:

Copy Question → Leave Test → Return → Choose Answer

Verbal Reasoning

Vocabulary, sentence completion, and verbal analogies.

Choose the word **OPPOSITE** to **Spontaneous**

10 points

Answer: Planned
Correct

Patterns detected:

Copy Question → Leave Test → Return → Choose Answer

Fill in the gaps:

> ***Sandra**: Look! Our neighbour's dog is on the _____!*
> ***Basil**: We need to take the dog to a _____ place! Let's go!*

10 points

Answer: road ... safe
Correct

Patterns detected:

Copy Question → Leave Test → Return → Choose Answer

LEMON to **YELLOW** is like:

Answer: Sour to Sweet
Incorrect
Correct answer: Barrel to Wooden

Patterns detected:

Copy Question → Leave Test → Return → Choose Answer

The word **SUNFLOWER** is encoded as **MOONLOWER**. How the ***BREAKEVEN*** word would be encoded?

Answer: Continueeven
Incorrect
Correct answer: Fixven

The word **GDKKN** is decoded as **HELLO**. What word is encoded as **ZFNMX**?

10 points

Answer: Agony

Correct

Spatial Reasoning

Figure classifications, figure analogies, and figure analysis.

There is a rule four shapes follow, but one doesn't. **Which shape does NOT follow the rule?**

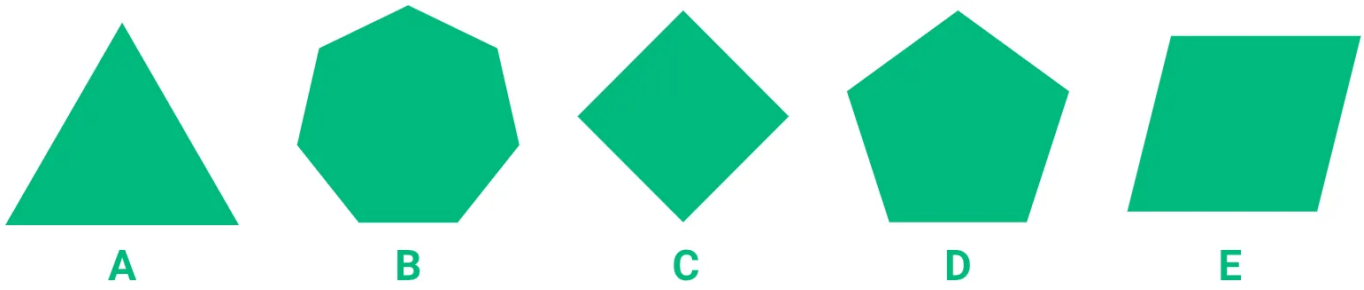

Answer: A

Incorrect

Correct answer: E

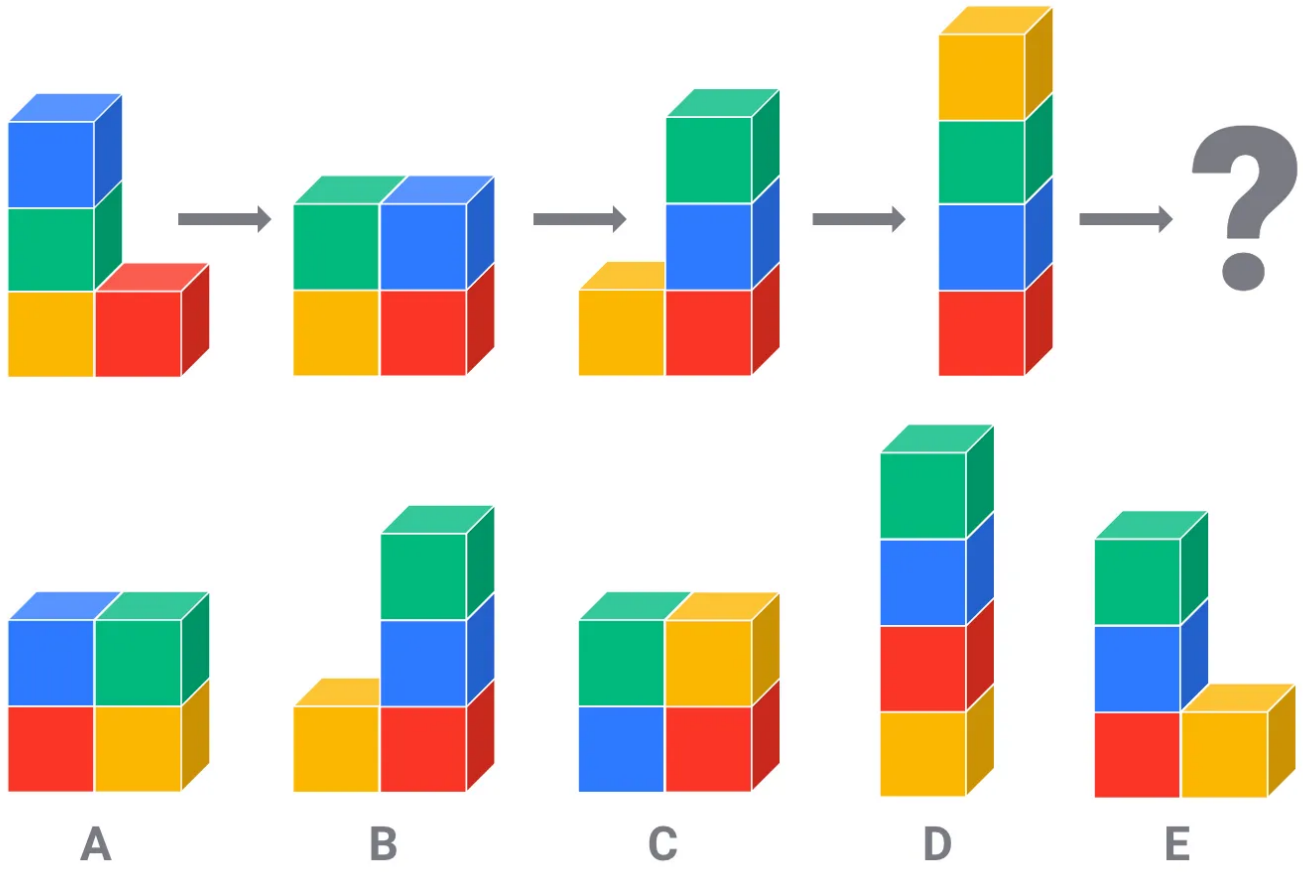

There is a sequence of actions with the colored cubes. **Continue the sequence.**

10 points

Answer: E

Correct

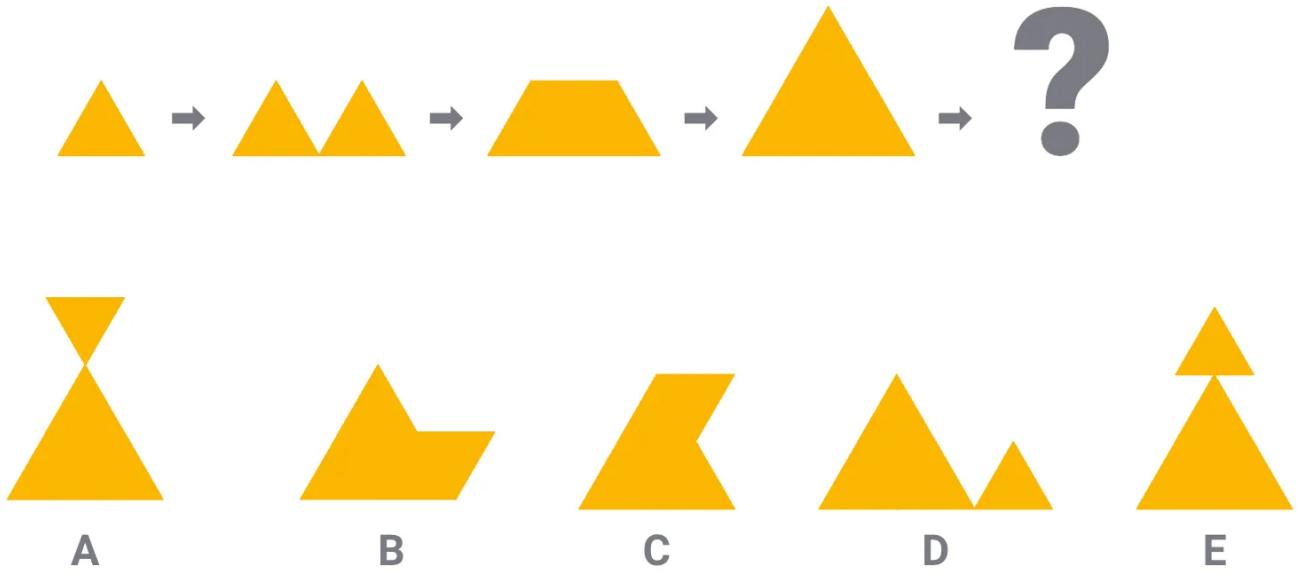

Continue the sequence

10 points

Answer: D

Correct

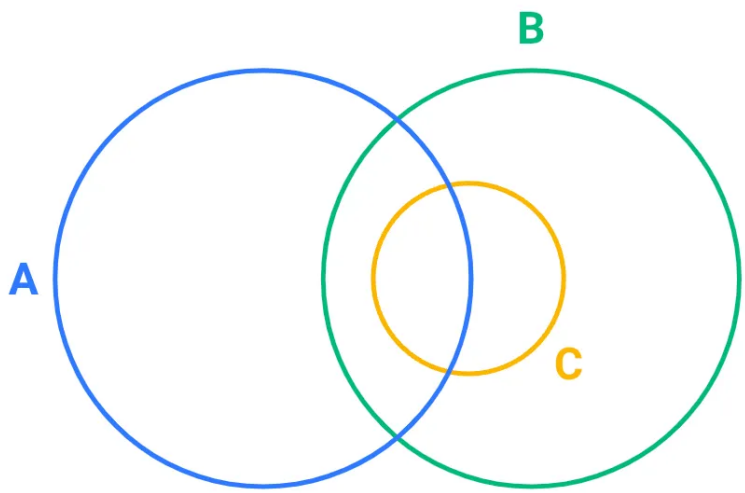

What may this diagram represent?

Answer: (A) Employees (B) Employers (C) Women

Incorrect

Correct answer: (A) Coins (B) Metal (C) Copper

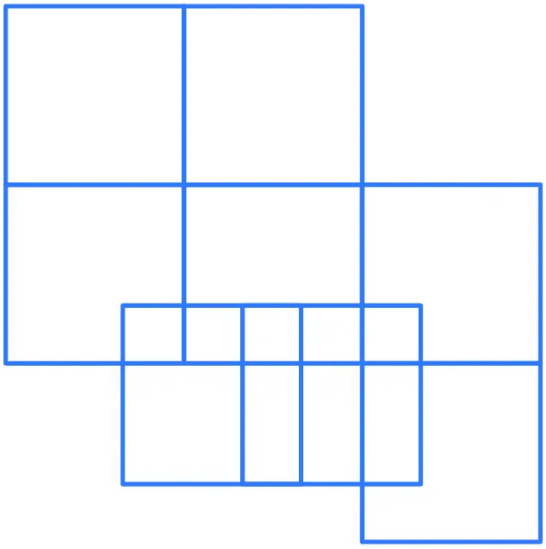

How many squares are on this picture?

Answer: 13

Incorrect

Correct answer: 17

Powered by Quilgo