SIGNAL PROCESSING FUNDAMENTALS Through NCERT

G. V. V. Sharma

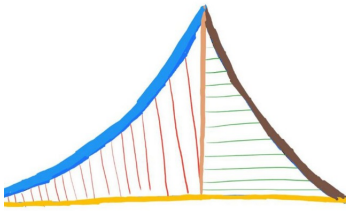

Copyright ©2024 by G. V. V. Sharma.

https://creativecommons.org/licenses/by-sa/3.0/

and

https://www.gnu.org/licenses/fdl-1.3.en.html

Contents

Introduction iii

1 Harmonics 1

2 Filters 31

3 Z-transform 37

4 Sequences 93

5 Contour Integration 133

6 Laplace Transform 177

7 Systems 183

A Convolution 185

B Z-transform 187

C Contour Integration 193

Introduction

This book introduces some concepts in signal processing through maths and physics problems in NCERT textbooks.

Chapter 1

Harmonics

1.0.

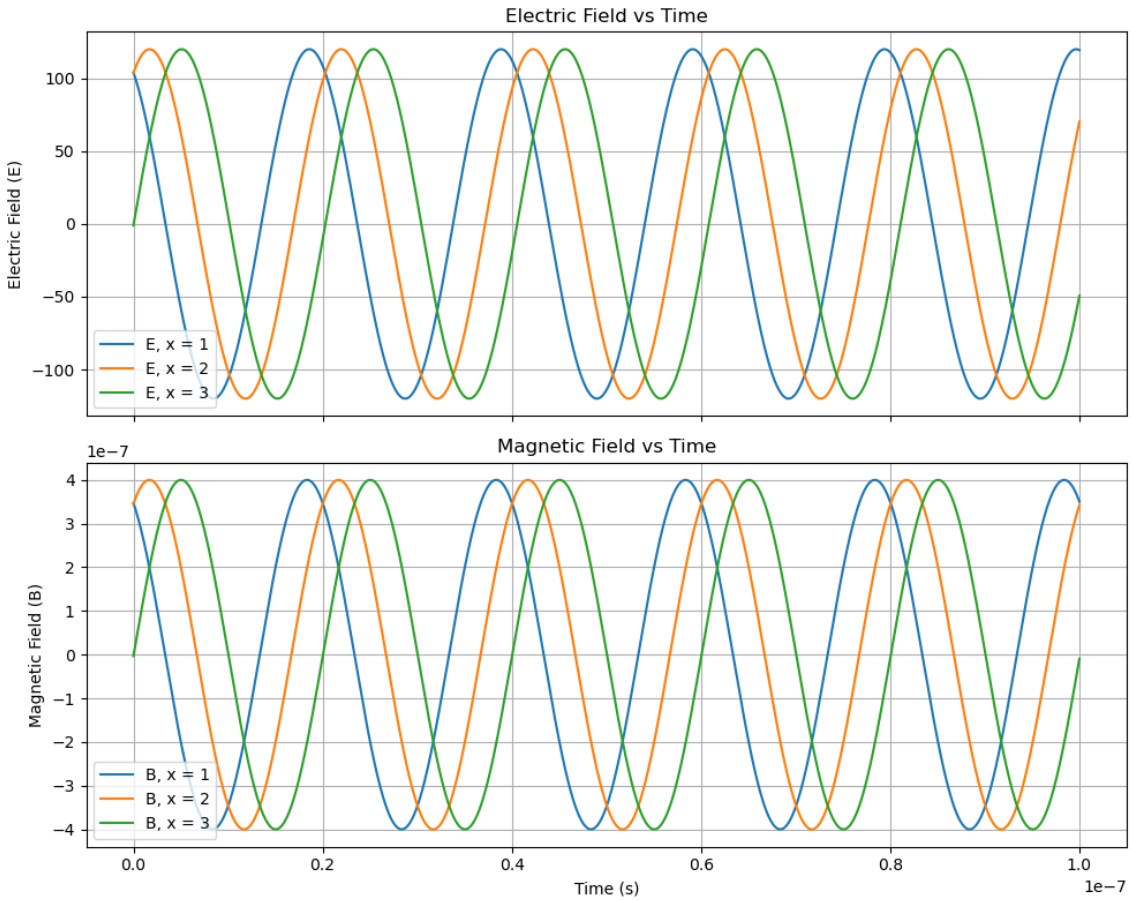

Figure 1.0.1: Graphs of **E** and **B**

1 Suppose that the electric field amplitude of an electromagnetic wave is $E_0 = 120\text{N/C}$ and that its frequency is $f = 50.0$ MHz.

(a) Determine, B_0, ω, k and λ

(b) Find expressions for $\mathbf{E}$ and $\mathbf{B}$

Solution:

Table 1.1: Input Parameters

Symbol	Description	value
f	frequency of source	50.0 MHz
E_0	Electric field amplitude	120 N/C
c	speed of light	3 x 10^8 m/s
$\mathbf{e_2}, \mathbf{e_3}$	Standard Basis vectors	N/A

Table 1.2: Formulae and Output

Symbol	Description	Formula	Value
$\mathbf{E}$	Electric field vector	$E_0 \sin(kx - 2\pi ft)\mathbf{e_2}$	$120 \sin[1.05x - 3.14\text{x}10^8 t]\mathbf{e_2}$
$\mathbf{B}$	Magnetic field vector	$B_0 \sin(kx - 2\pi ft)\mathbf{e_3}$	$(4x10^{-7}) \sin[1.05x - 3.14\text{x}10^8 t]\mathbf{e_3}$
B_0	Magnetic field strength	$\frac{E_0}{c}$	400nT
ω	Angular frequency	$2\pi f$	3.14 x 10^8m/s
k	Propagation constant	$\frac{2\pi f}{c}$	1.05rad/s
λ	Wavelength	$\frac{c}{f}$	6.0m

1.0.

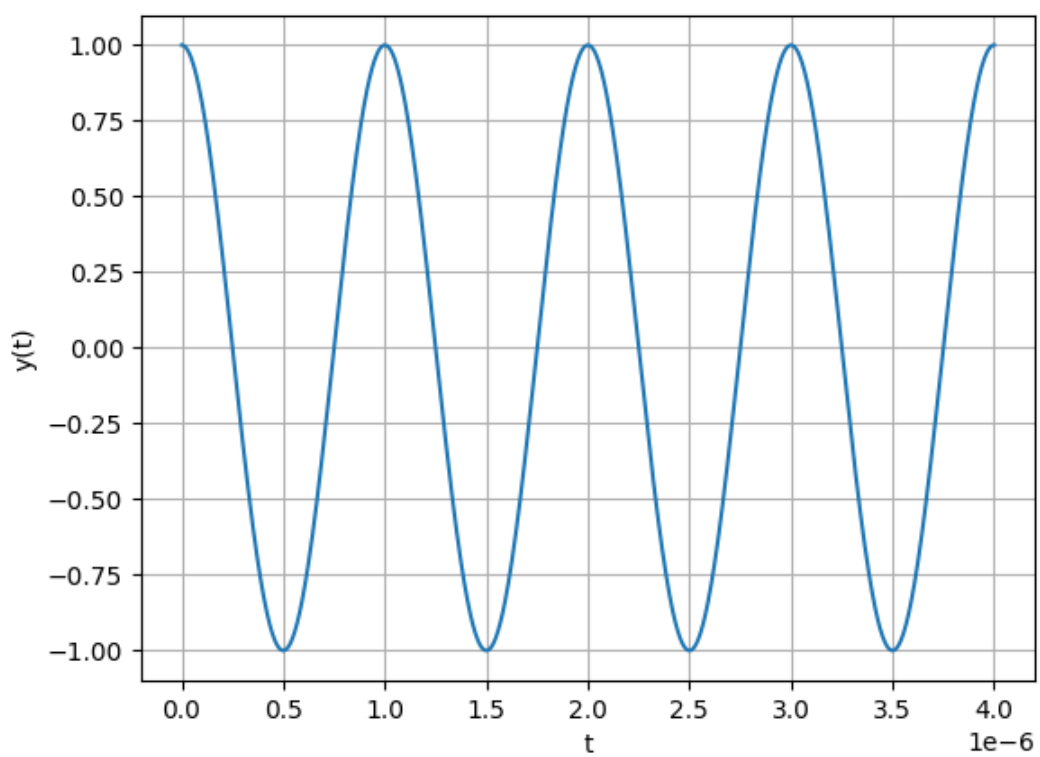

Figure 1.0.2: $y(t) = \cos\left(2\pi \times 10^9 t\right)$

2 A charged particle oscillates about its mean equilibrium position with a frequency of $10^9 Hz$. What is the frequency of the electromagnetic waves produced by the oscillator?

Solution:

Symbol	Value	Description
$y(t)$	$\cos(2\pi f_c t)$	Wave equation of electro-magnetic wave
f_c	10^9	Frequency of electromagnetic wave
t	seconds	Time

Table 1.0.2: Variable description

1.0.3 Given below are some functions of x and t to represent the displacement (transverse or longitudinal) of an elastic wave. State which of these represents (i) travelling wave, (ii) a stationary wave or (iii) none at all:

(a) $y = 2\cos(3x)\sin(10t)$

(b) $y = 2\sqrt{x - vt}$

(c) $y = 3\sin(5x - 0.5t) + 4\cos(5x - 0.5t)$

(d) $y = \cos x \sin t + \cos 2x \sin 2t$

Solution:

Let us assume an equation:

$$y = A(x)\cos\left(\omega t + \phi\left(x\right)\right) \tag{1.1}$$

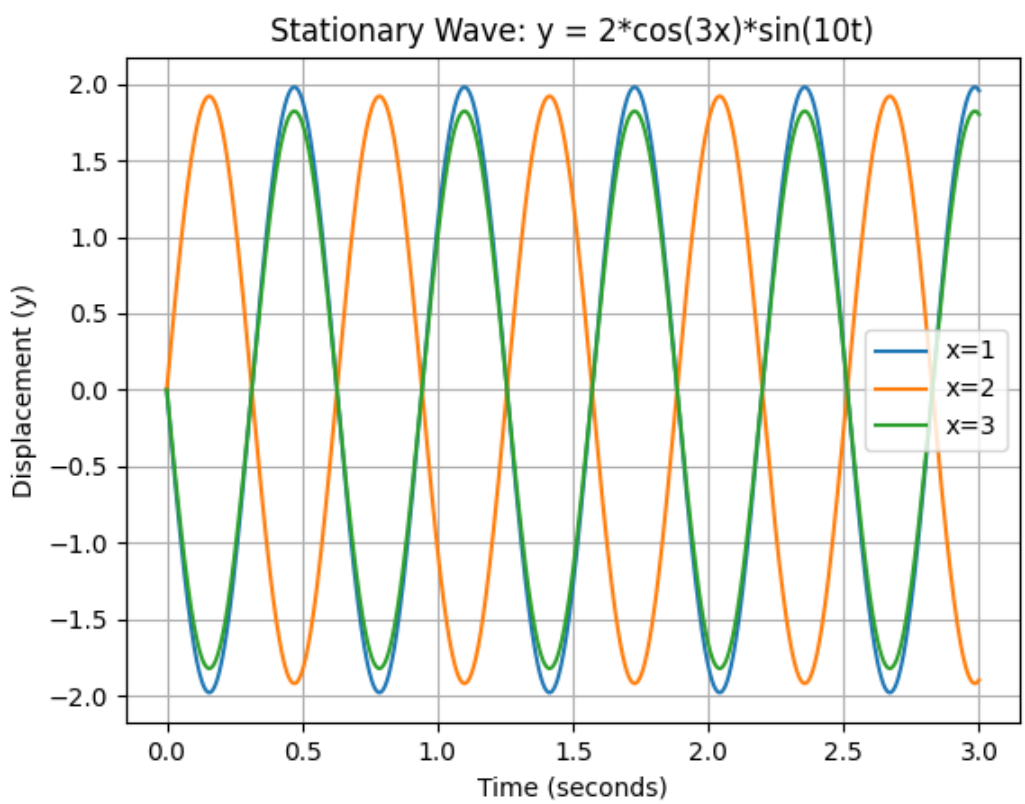

Figure 1.0.3: DIPLACEMENT vs TIME-graph1

Fig. 1.0.3 and Fig. 1.0.3 are self explanatory for stationary and travelling waves.Fig. 1.0.3 and Fig. 1.0.3 are neither stationary nor travelling waves.

TRAVELLING WAVE	STATIONARY WAVE
$y(x,t) = A\sin(kx \pm \omega t)$	$y(x,t) = A\sin kx \cos \omega t$

PARAMETERS	DEFINITION
A	Amplitude
ω	Angular Velocity
x	Position
k	Wavenumber

Table 1.0.3: Travelling wave *vs* Stationary wave

STATIONARY WAVE CONDITION	TRAVELLING WAVE CONDITION
(1) $A(x)$ should be a function of position x, and it can be expressed as $A(x) = A_0 cos(\omega t + \alpha)$ where A_0 is a constant, k is the wavenumber, x is the position and α is a phase constant.	(1) $A(x)$ should be a constant, and it can be expressed as $A(x) = A_0$ where A_0 is a constant number.
(2) $\phi(x)$ can be expressed as $\phi(x) = c$ where c is a constant.	(2) $\phi(x)$ represents a linear expression in x, and it can be expressed as $\phi(x) = kx + \theta$ where k is the wavenumber and θ is the phaseconstant.

Table 1.0.3: Travelling wave *vs* Stationary wave

1.0.

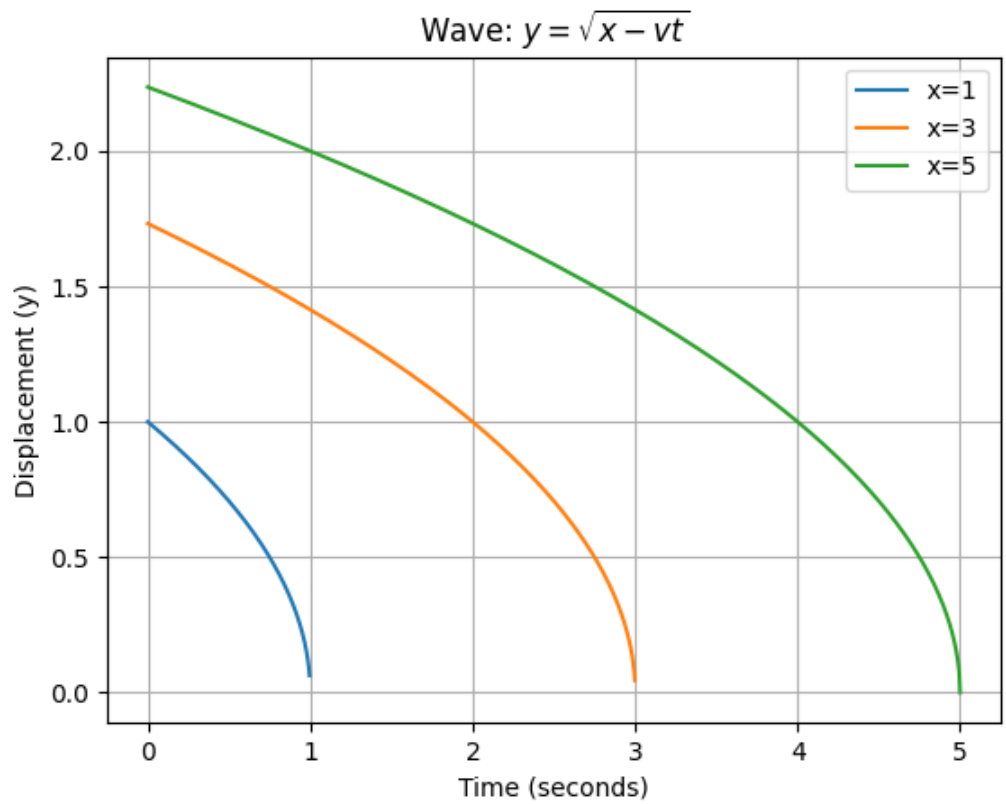

Figure 1.0.3: DIPLACEMENT vs TIME-graph2

Solution:

4 For the travelling harmonic wave $y(x,t) = 2.0\cos 2\pi(10t - 0.0080x + 0.35)$ where x and y are in cm and t in s. Calculate the phase difference between oscillatory motion of two points separated by a distance of

(a) $4m$

(b) $0.5m$

(c) $\lambda/2$

(d) $3\lambda/4$

$$(\Delta\theta) = (2\pi ft - kx_1 + \phi) - (2\pi ft - kx_2 + \phi) \tag{1.2}$$

$$= k\,(x_2 - x_1) \tag{1.3}$$

Parameter	**Description**	**Value**
$y(x_i, t)$	equation of harmonic wave	$A\cos(2\pi ft - kx_i + \phi)$
k	angular wave number	$2\pi\,(0.008)$
$\lambda = \dfrac{2\pi}{k}$	wavelength	$125\,cm$
f	frequency	10
A	amplitude	2.0
ϕ	phase constant	$2\pi\,(0.35)$
θ_i	phase of ith harmonic wave	$(2\pi ft - kx + \phi)$
x_i	position of ith harmonic wave	
t	time	
$x_2 - x_1$	path difference	$400\,cm$
		$50\,cm$
		$\dfrac{\lambda}{2}$
		$\dfrac{3\lambda}{4}$

Table 1.0.4: Given parameters list

Parameter	**Description**	**subquestion**	**Value**
$\Delta\theta$	$\theta_1 - \theta_2$	(a)	6.4π radians
		(b)	0.8π radians
		(c)	π radians
		(d)	$\dfrac{3\pi}{2}$ radians

Table 1.0.4: Phase differences

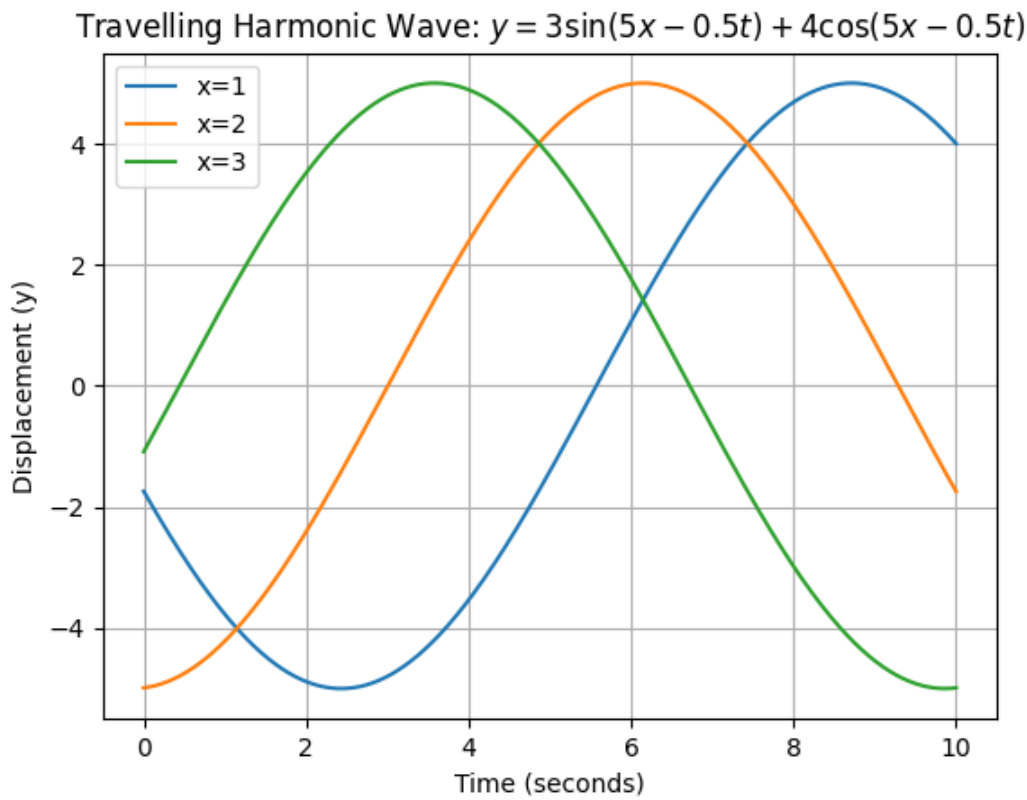

Figure 1.0.3: DIPLACEMENT *vs* TIME-graph3

1.0.5 (a) The peak voltage of an AC supply is 300 V. What is the rms voltage?

(b) The rms value of current in an AC circuit is 10 A. What is the peak current?

Solution:

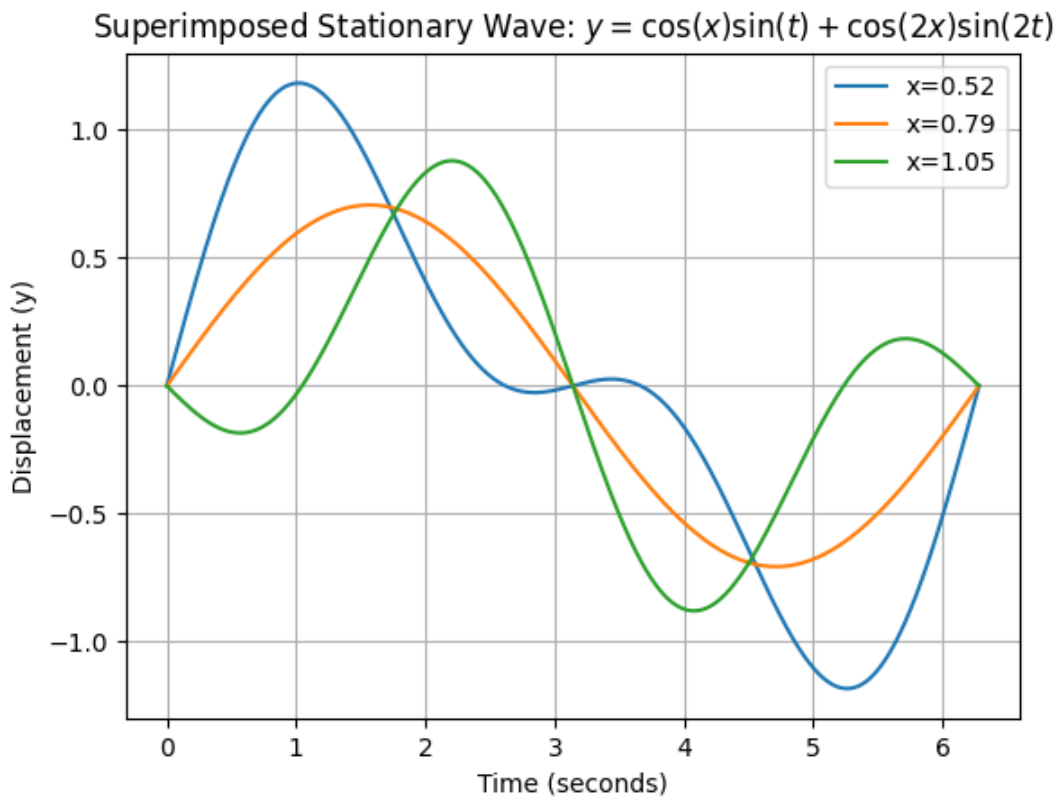

Figure 1.0.3: DIPLACEMENT vs TIME-graph4

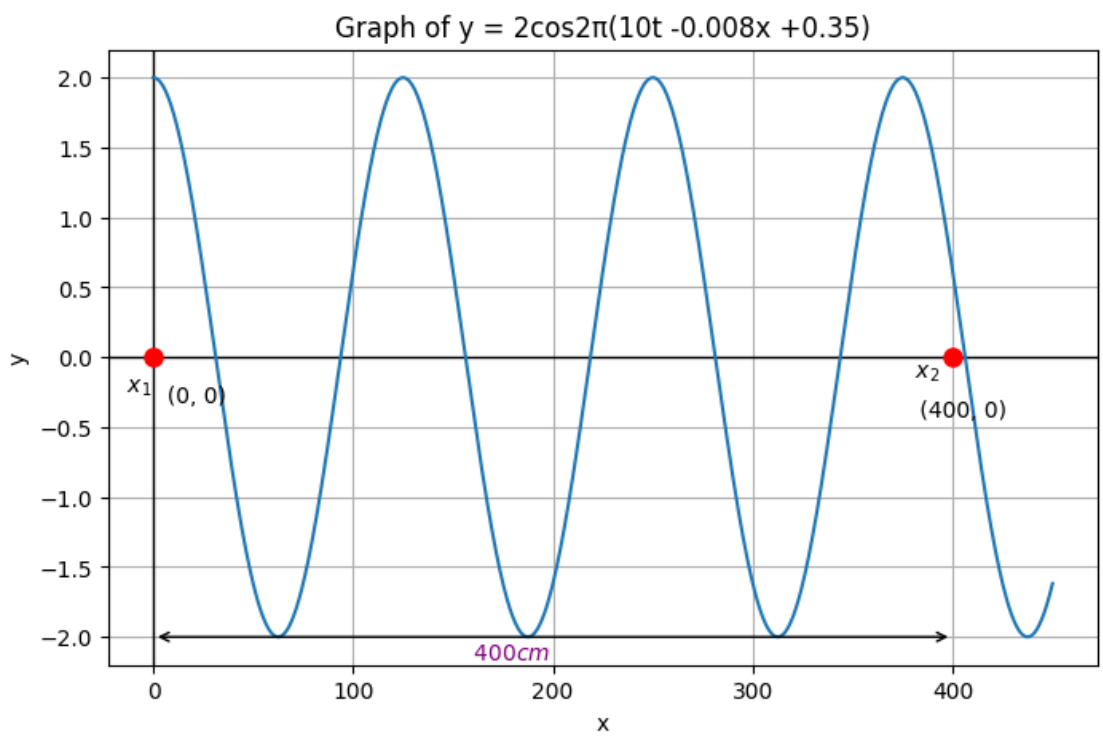

Figure 1.0.4:

(a)

$$V_{\text{rms}}^2 = \frac{1}{T}\int_0^T [V(t)]^2\,dt \tag{1.4}$$

$$= f\int_0^{\frac{1}{f}} V_0^2 \cdot \sin^2(2\pi f t + \phi)\,dt \tag{1.5}$$

$$= \frac{1}{2}V_0^2\left(1 - \frac{1}{f}\int_0^{\frac{1}{f}} \cos(4\pi f t + 2\phi)\,dt\right) \tag{1.6}$$

$$= \frac{1}{2}V_0^2\left(1 - \frac{1}{f}\left[\frac{\sin(4\pi f t + 2\phi)}{4\pi f}\right]_0^{\frac{1}{f}}\right) \tag{1.7}$$

$$= \frac{1}{2}V_0^2\left(1 - \frac{1}{f}\cdot\frac{\sin(4\pi + 2\phi) - \sin(0 + 2\phi)}{4\pi f}\right) \tag{1.8}$$

$$V_{\text{rms}} = \frac{V_0}{\sqrt{2}} \tag{1.9}$$

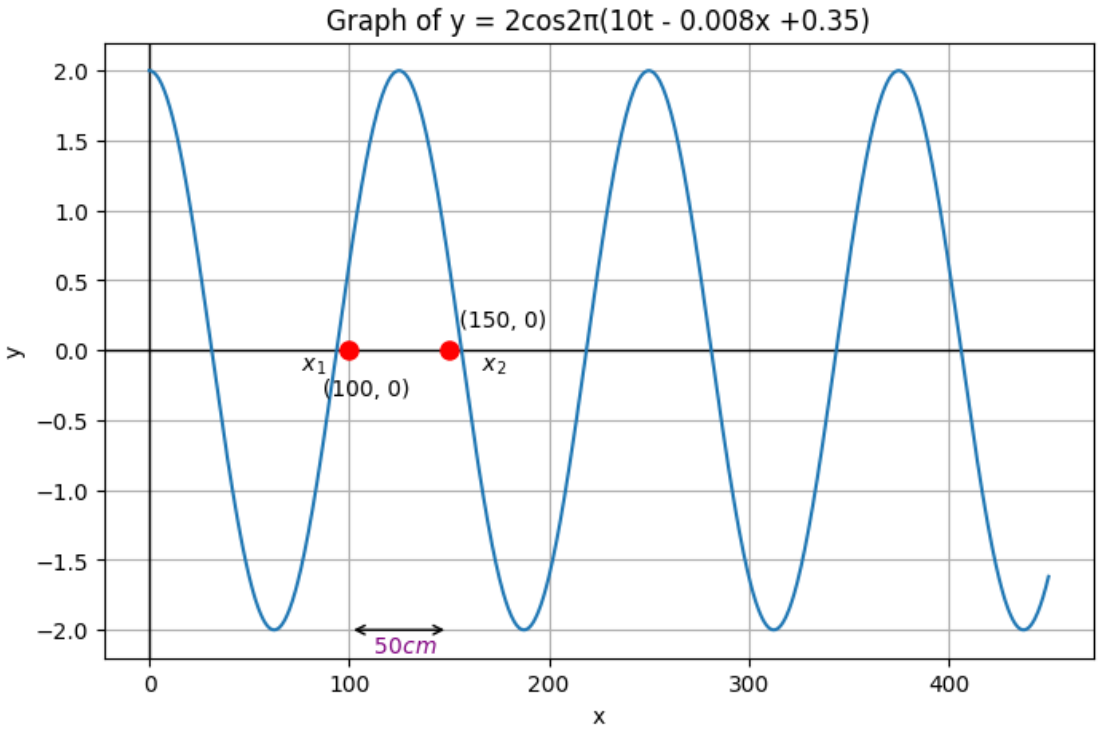

Figure 1.0.4:

To find the RMS voltage (V_{rms}) when the peak voltage (V_0) is 300V, you can use equation (1.9)

$$V_{\text{rms}} = \frac{300V}{\sqrt{2}} \approx 212.13V \tag{1.10}$$

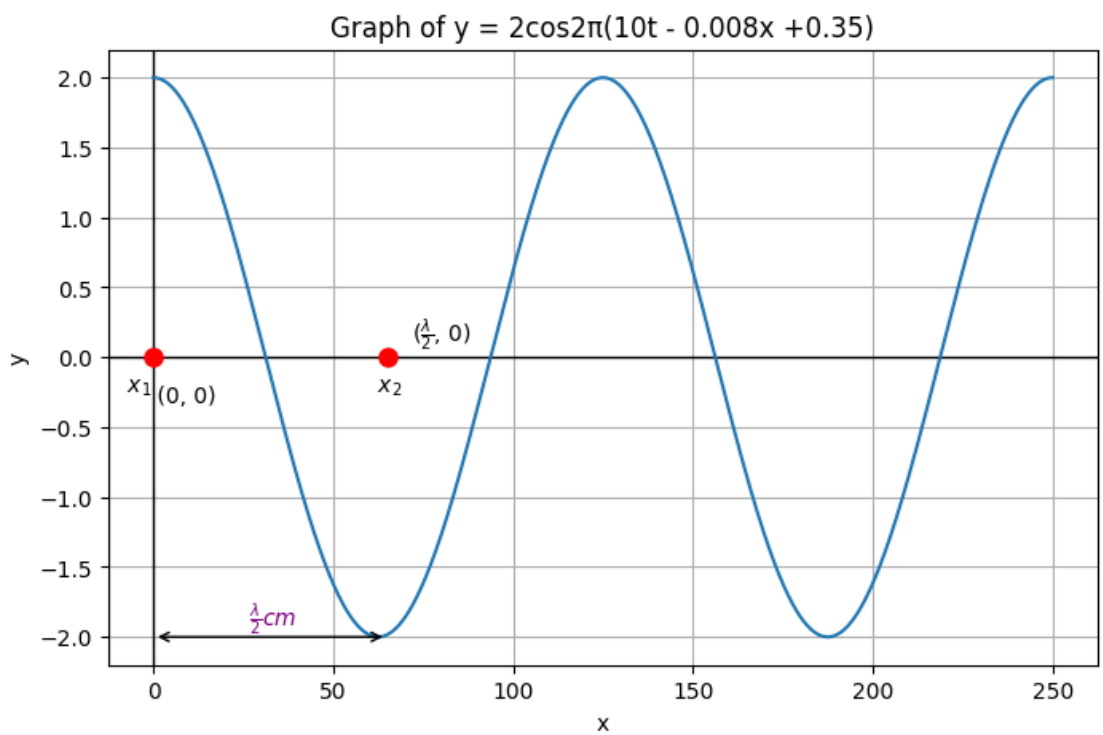

Figure 1.0.4:

(b)

$$I_{\text{rms}}^2 = \frac{1}{T}\int_0^T [I(t)]^2\,dt \tag{1.11}$$

$$= f\int_0^{\frac{1}{f}} I_0^2 \cdot \sin^2(2\pi f t + \phi)\,dt \tag{1.12}$$

$$= \frac{1}{2}I_0^2\left(1 - \frac{1}{f}\left[\frac{\sin(4\pi f t + 2\phi)}{4\pi f}\right]_0^{\frac{1}{f}}\right) \tag{1.13}$$

$$= \frac{1}{2}I_0^2\left(1 - \frac{1}{f}\cdot\frac{\sin(4\pi + 2\phi) - \sin(0 + 2\phi)}{4\pi f}\right) \tag{1.14}$$

$$I_{\text{rms}} = \frac{I_0}{\sqrt{2}} \tag{1.15}$$

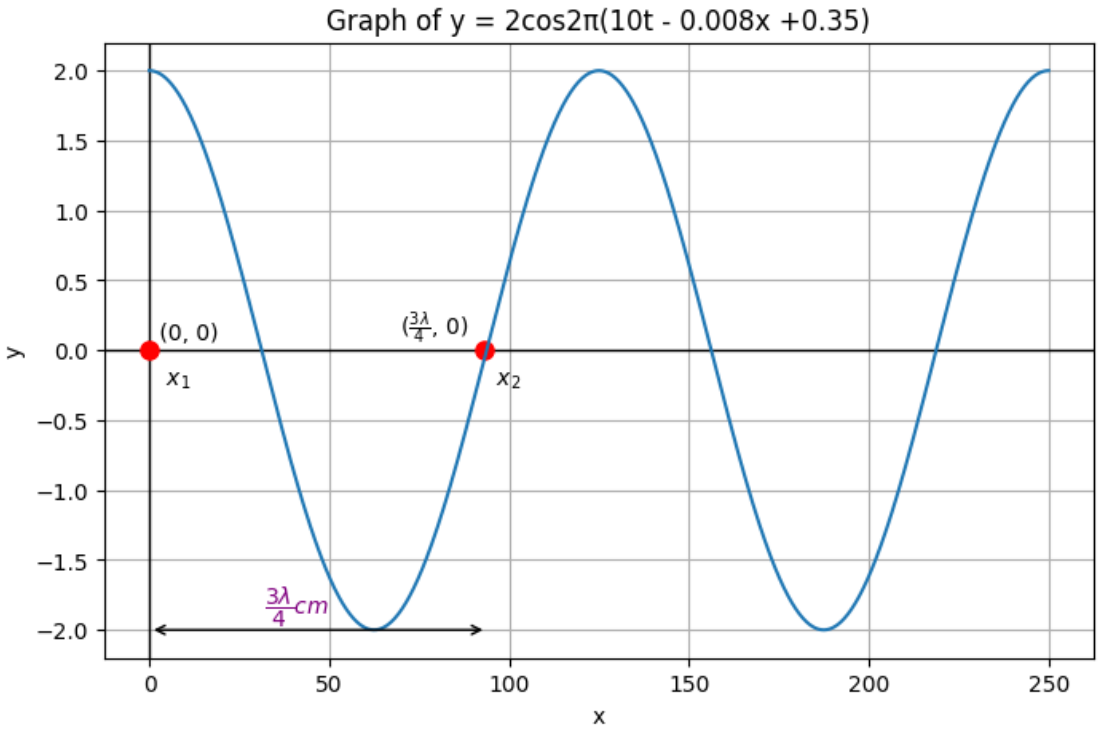

Figure 1.0.4:

To find the peak current (I_0) when the RMS current (I_{rms}) is given, you can use equation (1.15)

$$I_0 \approx 10\,\text{A} \times 1.414 \approx 14.14\,\text{A} \tag{1.16}$$

parameter	value	description
$V(t)$	$V_0 \cdot \sin(2\pi f t + \phi)$	voltage in terms of time
$I(t)$	$I_0 \cdot \sin(2\pi f t + \phi)$	current in terms of time
V_0	$300\,\mathrm{V}$	peak voltage
V_{rms}	$\sqrt{\frac{1}{T}\int_0^T [V(t)]^2\,dt}$	rms value of Voltage
I_{rms}	$10\,\mathrm{A}$	rms value of current
I_0	$\sqrt{2} \times I_{\mathrm{rms}}$	peak current
f	$50\,\mathrm{Hz}$	frequency of the sinusoidal wave
T	$0.02\,\mathrm{s}$	time period of sinusoidal wave

Table 1.0.5: Input Parameter Table

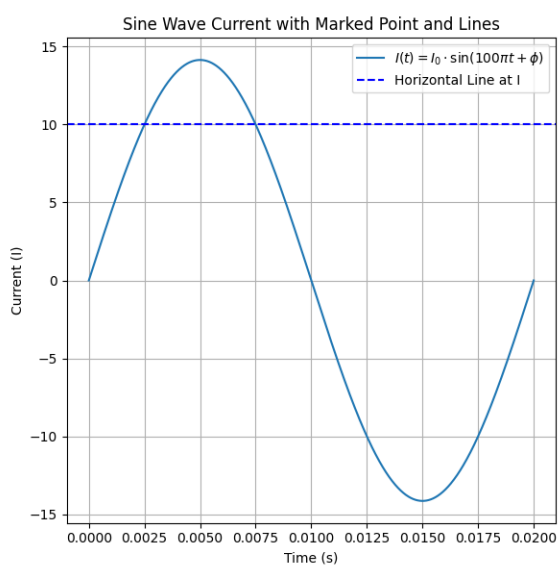

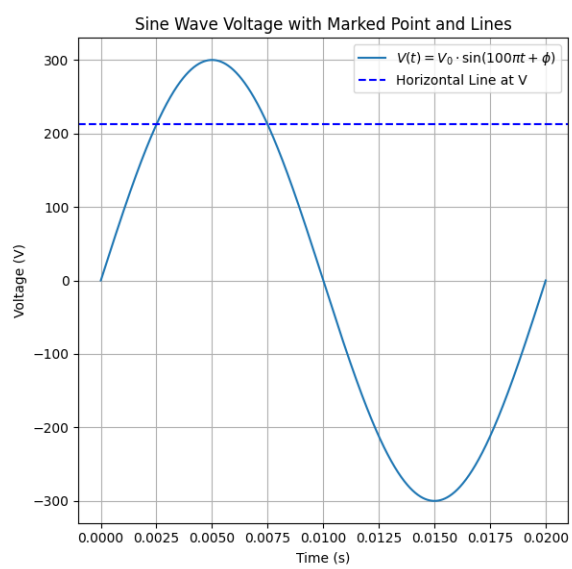

1.0.6 In Young's double-slit experiment using monochromatic light of wavelength λ, the intensity of light at a point on the screen where path difference is λ, is K units. What is the intensity of light at a point where path difference is $\lambda/3$?

Solution:

Parameter	**Description**	**Value**
$y_i\,(t)$	Equation of light from $S_{i^{\text{th}}}$	$A\sin(\omega t - kx_i)$
k	Wave number	$\frac{2\pi}{\lambda}$
I	Intensity of wave	$\propto A^2$
$\Delta x = x_1 - x_2$	Path difference	λ
		$\frac{\lambda}{3}$
K	Intensity of light at $\Delta x = \lambda$	
A	Amplitude of wave from source	
r	constant	$r \geq 0$

Table 1.0.6: Parameters

From Table 1.0.6:

$$y\,(t) = A\sin(2\pi ft - kx_1) + A\sin(2\pi ft - kx_2) \tag{1.17}$$

$$y\,(t) = 2A\cos\left(\frac{k\Delta x}{2}\right)\sin\left(2\pi ft - \frac{k(x_1 + x_2)}{2}\right) \tag{1.18}$$

From Table 1.0.6 and equation (1.18):

$$\therefore I \propto 4A^2\cos^2\left(\frac{k\Delta x}{2}\right) \tag{1.19}$$

From Table 1.0.6 and equation (1.19):

$$\frac{K}{I_r} = \frac{4A^2\cos^2\left(\frac{2\pi}{2}\right)}{4A^2\cos^2\left(\frac{\pi}{3}\right)} \implies I_r = \frac{K}{4} \tag{1.20}$$

Hence, the Intensity of light at a point where path difference is $\frac{\lambda}{3}$ is $\frac{K}{4}$ units.

Parameter	**Description**	**Value**
I_r	Net Intensity of light at $\Delta x = \frac{\lambda}{3}$	$\frac{K}{4}$

Table 1.0.6:

Assuming $\Delta x = r\lambda$,

From equation (1.19):

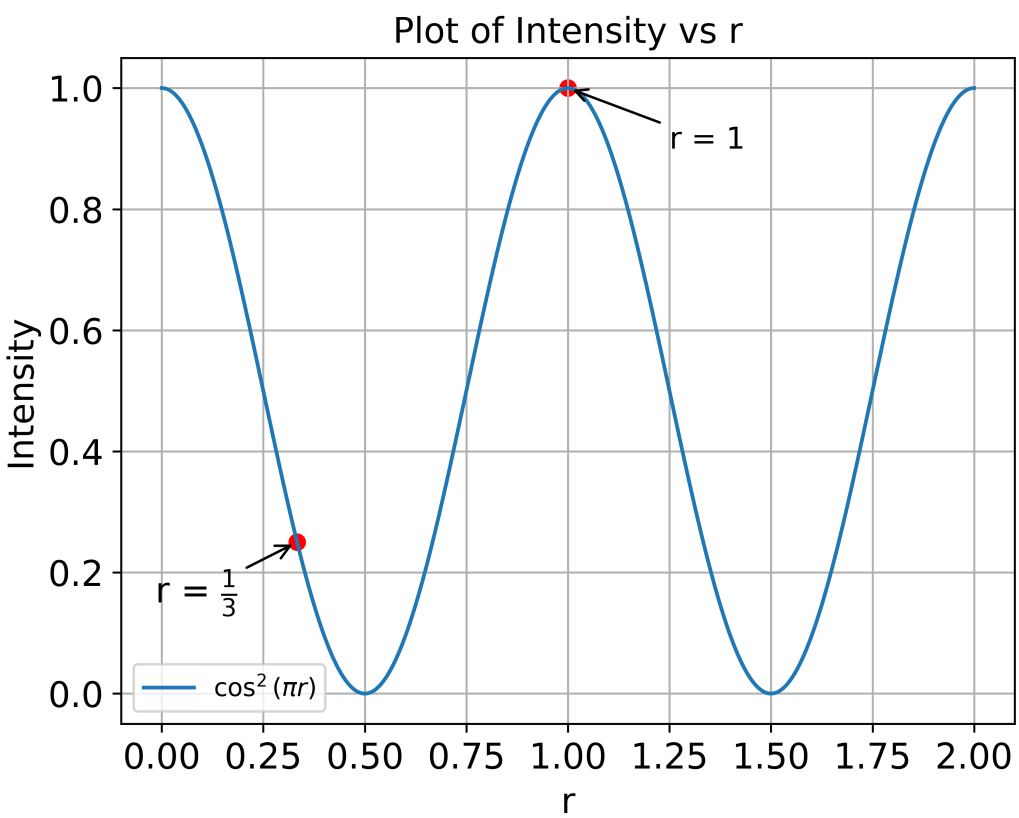
Plot of Intensity vs r
Intensity
r
1.0
0.8
0.6
0.4
0.2
0.0
0.00
0.25
0.50
0.75
1.00
1.25
1.50
1.75
2.00
r = 1
r = $\frac{1}{3}$
$\cos^2(\pi r)$

Figure 1.0.6:

1.0.7 In a plane electromagnetic wave, the electric field oscillates sinusoidally at a frequency of 2.0 x 10^{10} Hz and amplitude 48 Vm^{-1}.

(a) What is the wavelength of the wave?

(b) What is the amplitude of the oscillating magnetic field?

(c) Show that the average energy density of the **E** field equals the average energy density of the **B** field. [$c = 3$ x $10^8 ms^{-1}$]

1.0.8 (a) For the wave on the string $y(x,t) = 0.06\sin(\frac{2\pi x}{3})\cos(120\pi t)$, do all the points on the string oscillate with the same (a)frequency , (b)phase , (c)amplitude ? Explain your answers.

(b) What is the amplitude of a point 0.375m away from one end?

Solution:

1.0.9 A transverse harmonic wave on a string is described by

$$y(x,t) = 3.0 \sin\left(36t + 0.018x + \frac{\pi}{4}\right) \tag{1.21}$$

where x and y are in cm and t in s. The positive direction of x is from left to right.

(a) Is this a travelling wave or a stationary wave? If it is travelling, what are the speed and direction of its propogation?

(b) What are its amplitude and frequency?

(c) What is the initial phase at the origin?

(d) What is the least distance between two succesive crests in the wave?

Solution:

1.0.10 In deriving the single slit diffraction pattern, it was stated that the intensity is zero at angles of $\frac{n\lambda}{a}$. Justify this by suitably dividing the slit to bring out the cancellation.

Solution:

1.0.11 A 60 μ F capacitor is connected to a 110 V, 60 Hz ac supply. Determine the rms value of the current in the circuit.

Solution:

1.0.12 A charged $30\mu F$ capacitor is connected to a $27mH$ inductor. What is the angular frequency of free oscillations of the circuit?

Solution:

1.0.13 Obtain the resonance frequency of a series LCR circuit with $L = 2.0\,H$, $C = 32\,\mu F$, and $R = 10\,\Omega$. What is the Q-value of the circuit.

Solution:

1.0.14 A charged 30 μF capacitor is connected to a 27 mH inductor. Suppose the initial charge on the capacitor is 6mC.What is the total energy stored in the circuit initially? What is the total energy at later time?

Solution:

1.0.15 A wire stretched between two rigid supports vibrates in its fundamental mode with a frequency of 45 Hz. The mass of the wire is 3.5×10^{-2} kg, and its linear mass density is 4.0×10^{-2} kg/m. The length of the wire is 0.875 m. Determine the speed of a transverse wave on the string and the tension in the string.

Solution:

1.0.

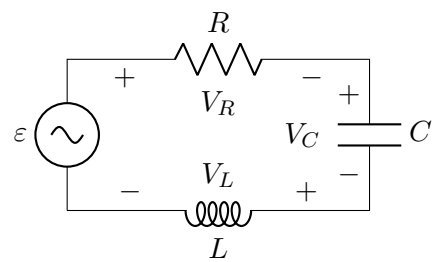

16 The given figure shows a series LCR circuit connected to a variable frequency 230 V source.

L = 5.0 H, C = 80 μF, R = 40 Ω.

(a) Determine the source frequency which drives the circuit in resonance.

(b) Obtain the impedance of the circuit and the amplitude of current at the resonating frequency.

(c) Determine the rms potential drops across the three elements of the circuit. Show that the potential drop across the LC combination is zero at the resonating frequency.

Solution:

1.0.17 Q23) A narrow sound pulse (for example, a short pip by a whistle) is sent across a medium.

(a) Does the pulse have a definite (i) frequency, (ii) wavelength, (iii) speed of propagation?

(b) If the pulse rate is 1 after every 20 s, (that is the whistle is blown for a split of second after every 20 s), Is the frequency of note produced by whistle equal to 1/20 or 0.05 Hz ?

Solution:

1.0.18 Suppose that the electric field part of an electromagnetic wave in vacuum given as

$\mathbf{E} = \{(3.1\text{N/C})\cos[(1.8\text{ rad/m})y + (5.4\times10^{6}\text{rad/s})t]\}\hat{\imath}$

(a) What is the direction of propagation ?

(b) What is the wavelength ?

(c) What is the frequency ?

(d) What is the amplitude of the magnetic field part of the wave?

(e) Write an expression for the magnetic field part of the wave.

Solution:

1.0.19 A 44 mH inductor is connected to 220 V, 50 Hz ac supply. Determine the rms value of the current in the circuit.

Solution:

1.0.20 The 6563 Å Hα line emitted by hydrogen in a star is found to be redshifted by 15 Å. Estimate the speed with which the star is receding from the Earth. **Solution:**

1.0.21 What is the Brewster angle for air to glass transition?(Refractive index of glass =1.5)

Solution:

Chapter 2

Filters

2.0.1 An LC circuit contains a $50\mu H$ inductor and a $50\mu F$ capacitor with an initial charge of $10mC$. The resistance of the circuit is negligible. Let the instant the circuit is closed by $t = 0$.

a) What is the total energy stored initially? Is it conserved during LC oscillations?

b) What is the natural frequency of the circuit?

c) At what time is the energy stored **(i)** completely electrical (i.e., stored in the capacitor)? **(ii)** completely magnetic (i.e., stored in the inductor)?

d) At what times is the total energy shared equally between the inductor and the capacitor?

e) If a resistor is inserted in the circuit, how much energy is eventually dissipated as heat?

(NCERT-Physics 12.7 12Q)

Solution:

2.0.2 Obtain the resonant frequency and Q-factor of a series LCR circuit with $L = 3.0\,H$, $C = 27\,\mu F$, and $R = 7.4\,\Omega$. It is desired to improve the sharpness of the resonance of the circuit by reducing its 'full width at half maximum' by a factor of 2. Suggest a suitable way.

Solution: Given parameters are:

Symbol	**Value**	**Description**
L	$3.0\,\mathrm{H}$	Inductance
C	$27\,\mu\mathrm{F}$	Capacitance
R	$7.4\,\Omega$	Resistance
Q		Quality Factor: ratio of voltage across inductor or capacitor to that across the resistor at resonance
ω_0	$\frac{1}{\sqrt{LC}}$	Angular Resonant Frequency

Table 2.1: Given Parameters

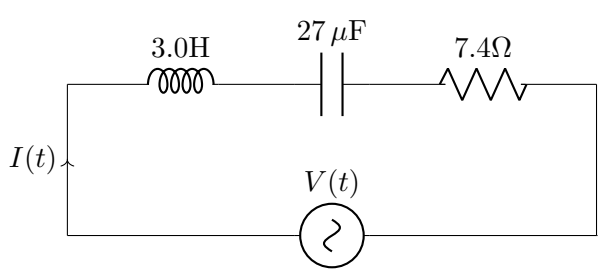

Figure 2.1: LCR Circuit

(a) Frequency Response of the Circuit

From Kirchhoff's Voltage Law (KVL):

$$V(t) = V_R + V_L + V_C \tag{2.1}$$

Using reactances from Fig. 2.2,

$$V(s) = RI(s) + sLI(s) + \frac{1}{sC}I(s) \tag{2.2}$$

$$= I(s)\left(R + Ls + \frac{1}{sC}\right) \tag{2.3}$$

$$\implies I(s) = \frac{V(s)}{\left(R + Ls + \frac{1}{sC}\right)} \tag{2.4}$$

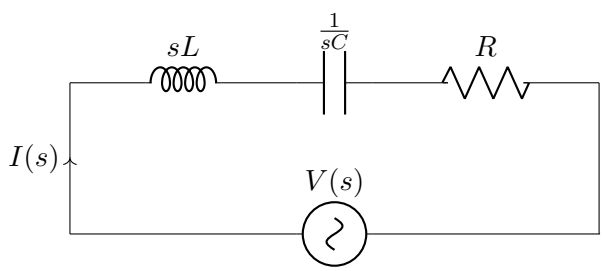

Figure 2.2: LCR Circuit

At resonance, the circuit becomes purely resistive. The reactances of capacitor

and inductor cancel out as follows:

$$Ls + \frac{1}{sC} = 0 \tag{2.5}$$

$$\implies s = j\frac{1}{\sqrt{LC}} \tag{2.6}$$

s can be expressed in terms of angular resonance frequency as

$$s = j\omega_0 \tag{2.7}$$

Comparing (2.6) and (2.7), we get

$$\omega_0 = \frac{1}{\sqrt{LC}} \tag{2.8}$$

(b) Quality Factor

i. Using voltage across inductor,

$$Q = \left(\frac{V_L}{V_R}\right)_{\omega_0} = \frac{|sLI(s)|}{|RI(s)|} \tag{2.9}$$

$$= \frac{1}{\sqrt{LC}}\frac{L}{R} \tag{2.10}$$

$$= \frac{1}{R}\sqrt{\frac{L}{C}} \tag{2.11}$$

ii. Using voltage across capacitor,

$$Q = \left(\frac{V_C}{V_R}\right)_{\omega_0} = \frac{\left|\frac{I(s)}{sC}\right|}{|RI(s)|} \tag{2.12}$$

$$= \frac{\sqrt{LC}}{RC} \tag{2.13}$$

$$= \frac{1}{R}\sqrt{\frac{L}{C}} \tag{2.14}$$

(c)

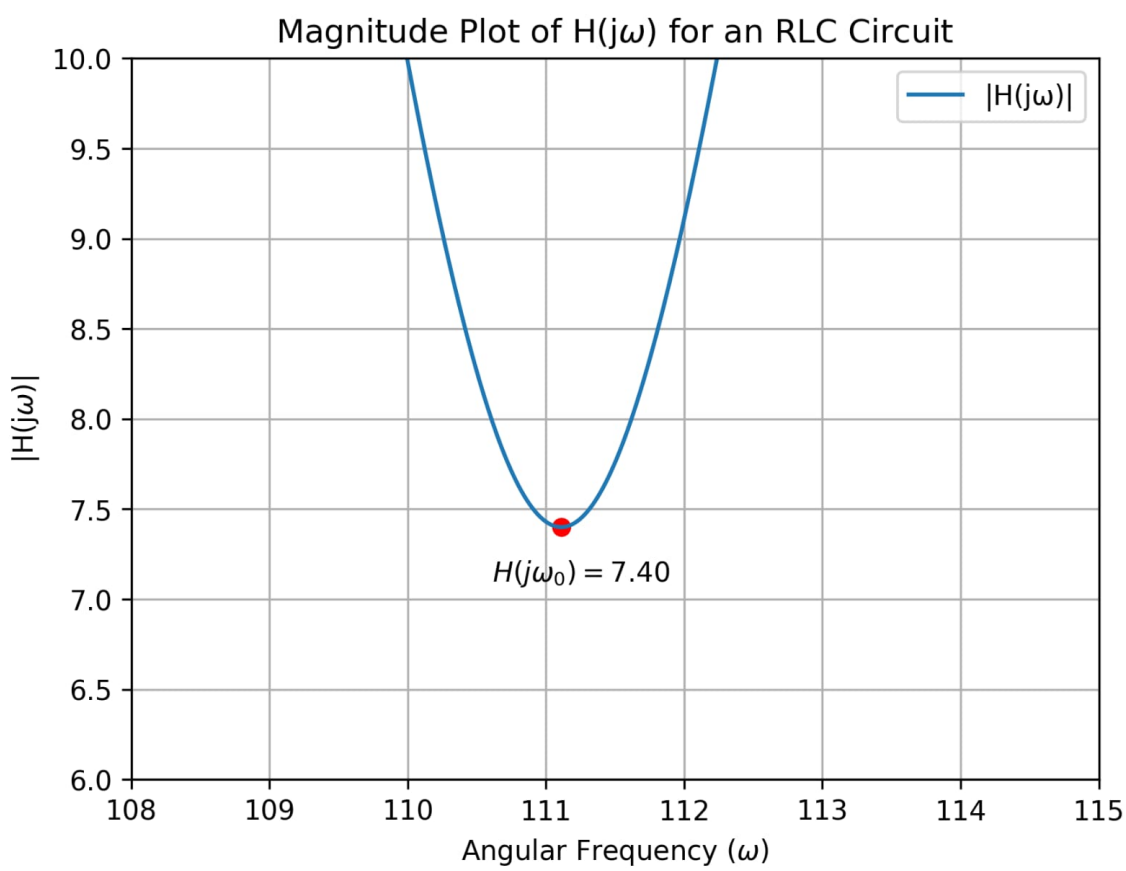

Figure 2.3: Impedance vs ω (using values in Table 2.1)

Plot of Impedance vs Angular Frequency

Impedance is defined as

$$H(s) = \frac{V(s)}{I(s)} \tag{2.15}$$

Using (2.4),

$$H(s) = R + sL + \frac{1}{sC} \tag{2.16}$$

$$\implies H(j\omega) = R + j\omega L + \frac{1}{j\omega C} \tag{2.17}$$

$$\implies |H(j\omega)| = \sqrt{R^2 + \left(\omega L - \frac{1}{\omega C}\right)^2} \tag{2.18}$$

2.0.3 A circuit containing a $80mH$ inductor and a $60\mu F$ capacitor in series is connected to a $230V$, $50Hz$ supply. A resistance of 15Ω is connected in series. Obtain the average power transferred to each element of the circuit, and the total power absorbed.

Solution:

2.0.4 A series LCR circuit with $L = 0.12H$ $C = 480nF$ $R = 23\Omega$ is connected to a $230V$ variable frequency supply.

(a) What is the source frequency for which current amplitude is maximum? Obtain this maximum value.

(b) What is the source frequency for which the average power absorbed by the circuit is maximum? Obtain the value of this maximum power.

(c) For which frequencies of the source is the power transferred to the circuit half the power at resonant frequency? What is the current amplitude at these frequencies?

(d) What is the Q-factor of the given circuit?

Solution:

Chapter 3

Z-transform

3.0.1 The 4th term of a G.P. is square of its second term, and the first term is -3. Determine its 7th term.

Solution:

Variable	**Description**	**value**
$x(0)$	first term of G.P.	-3
r	Common ratio of G.P.	?
$x(n)$	general term of the G.P.	$x\left(0\right)r^{n}$
$x\left(3\right)$	fourth term	$\left[x\left(1\right)\right]^{2}$
$u\left(n\right)$	unit step function	-

Table 3.1: A Table with input parameters

from Table 3.1

$$x\left(0\right)r^{3} = \left(x\left(0\right)r^{1}\right)^{2} \tag{3.1}$$

$$= x\left(0\right)^{2}r^{2} \tag{3.2}$$

$$\implies r = x\left(0\right) \tag{3.3}$$

$$= -3 \tag{3.4}$$

general term

$$x(n) = x(0)\, r^n u(n) \tag{3.5}$$

$$= (-3)^{n+1}\, u(n) \tag{3.6}$$

The 7th term of the sequence will be:

$$x(6) = (-3)(-3)^6 \tag{3.7}$$

$$= -2187 \tag{3.8}$$

Z transform of the given G.P is:

$$X(z) = \frac{x(0)}{1 - rz^{-1}} = \frac{-3}{1 + 3z^{-1}}. \quad |z| > 3 \tag{3.9}$$

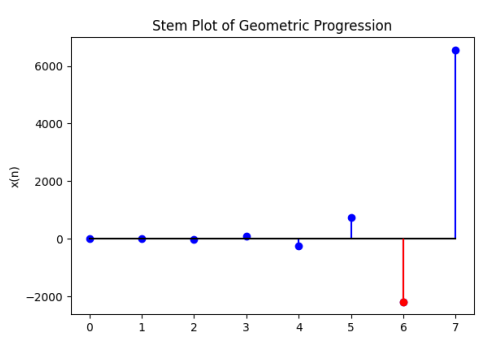

Figure 3.1: Graph showing first 8 terms of the GP

3.0.2 Show that

$$\frac{1 \times 2^2 + 2 \times 3^2 + \cdots + n \times (n+1)^2}{1^2 \times 2 + 2^2 \times 3 + \cdots + n^2 \times (n+1)} = \frac{3n+5}{3n+1}$$

Solution:

Parameter	**Description**	**Value**
n	Integer	.... -2,-1,0,1, 2, ...
$x_1(n)$	General term of Numerator	$\left(n^3 + 5n^2 + 8n + 4\right) \cdot u\left(n\right)$
$x_2(n)$	General Term of Denominator	$\left(n^3 + 4n^2 + 5n + 2\right) \cdot u\left(n\right)$
$y_1\left(n\right)$	Sum of terms of numerator	?
$y_2\left(n\right)$	Sum of terms of denominator	?
$U(z)$	z-transform of $u(n)$	$\frac{1}{1-z^{-1}}, \{z \in \mathbb{C} : \lvert z\rvert > 1\}$
ROC	Region of convergence	$\{z : \left\lvert\sum_{n=-\infty}^{\infty} x(n) z^{-n}\right\rvert < \infty\}$

Table 1: Parameter Table

1. <u>Analysis of Numerator:</u>

$$X_1\left(z\right) = \sum_{n=-\infty}^{\infty} x_1\left(n\right) z^{-n} \tag{3.10}$$

$$= \sum_{n=-\infty}^{\infty} \left(n^3 + 5n^2 + 8n + 4\right) u\left(n\right) z^{-n} \tag{3.11}$$

Using results of equations (B.3.2) to (B.3.5) we get:

$$\therefore X_1\left(z\right) = \frac{4 + 2z^{-1}}{\left(1 - z^{-1}\right)^4}, \lvert z\rvert > 1 \tag{3.12}$$

From (A.3.2)

$$y_1(n) = x_1(n) * u(n) \tag{3.13}$$

$$Y_1(z) = X_1(z)\,U(z) \tag{3.14}$$

$$= \frac{4+2z^{-1}}{(1-z^{-1})^5}, |z| > 1 \tag{3.15}$$

Using partial fractions:

$$\begin{aligned} Y_1(z) = & \frac{22z^{-1}}{(1-z^{-1})} + \frac{48z^{-2}}{(1-z^{-1})^2} + \frac{52z^{-3}}{(1-z^{-3})^3}, \\ & + \frac{28z^{-4}}{(1-z^{-1})^4} + \frac{6z^{-5}}{(1-z^{-1})^5} + 4, |z| > 1 \end{aligned} \tag{3.16}$$

Substituting results of equation (B.4.6) to (B.4.9) in equation (3.16):

$$y_1(n) = \frac{3n^4 + 26n^3 + 81n^2 + 106n + 48}{12} u(n) \tag{3.17}$$

$$= \frac{(3n+8)(n+1)(n+2)(n+3)}{12} u(n) \tag{3.18}$$

2. <u>Analysis of Denominator:</u>

$$X_2(z) = \sum_{n=-\infty}^{\infty} x_2(n)\, z^{-n} \tag{3.19}$$

$$= \sum_{n=-\infty}^{\infty} \left(n^3 + 4n^2 + 5n + 2\right) u(n)\, z^{-n} \tag{3.20}$$

Using results of equation (B.3.2) to (B.3.5) we get:

$$\therefore X_2(z) = \frac{2+4z^{-1}}{(1-z^{-1})^4}, |z| > 1 \tag{3.21}$$

From (A.3.2)

$$y_2(n) = x_2(n) * u(n) \tag{3.22}$$

$$Y_2(z) = X_2(z)\,U(z) \tag{3.23}$$

$$= \frac{2+4z^{-1}}{(1-z^{-1})^5}, |z| > 1 \tag{3.24}$$

Using partial fractions:

$$\begin{aligned} Y_2(z) = & \frac{14z^{-1}}{(1-z^{-1})} + \frac{36z^{-2}}{(1-z^{-1})^2} + \frac{44z^{-3}}{(1-z^{-3})^3} \\ & + \frac{26z^{-4}}{(1-z^{-1})^4} + \frac{6z^{-5}}{(1-z^{-1})^5} + 2, |z| > 1 \end{aligned} \tag{3.25}$$

Substituting results of equation (B.4.6) to (B.4.9) in equation (3.25):

$$y_2(n) = \frac{3n^4 + 22n^3 + 57n^2 + 62n + 24}{12} u(n) \tag{3.26}$$

$$= \frac{(3n+4)(n+1)(n+2)(n+3)}{12} u(n) \tag{3.27}$$

As the sequence start from $n = 0$, in RHS of question n should be replaced by $n+1$:

$$\frac{y_1(n)}{y_2(n)} = \frac{3n+8}{3n+4} \tag{3.28}$$

Hence Prooved.

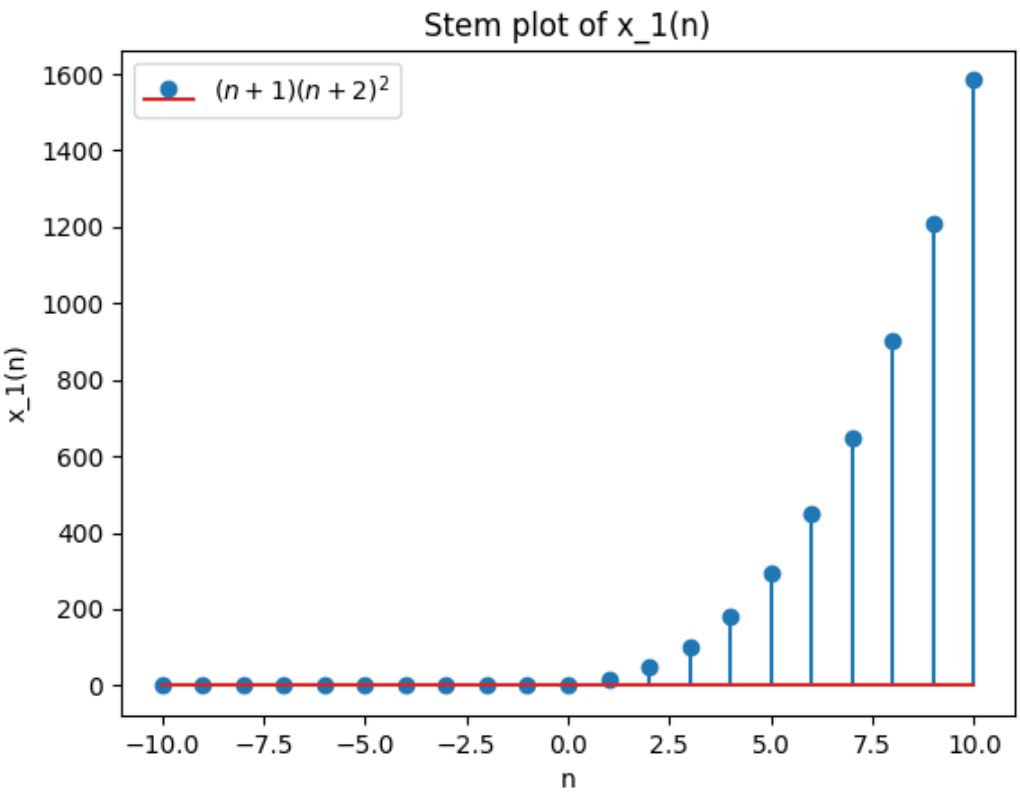

Figure 3.2: Stem Plot of $x_1(n)$

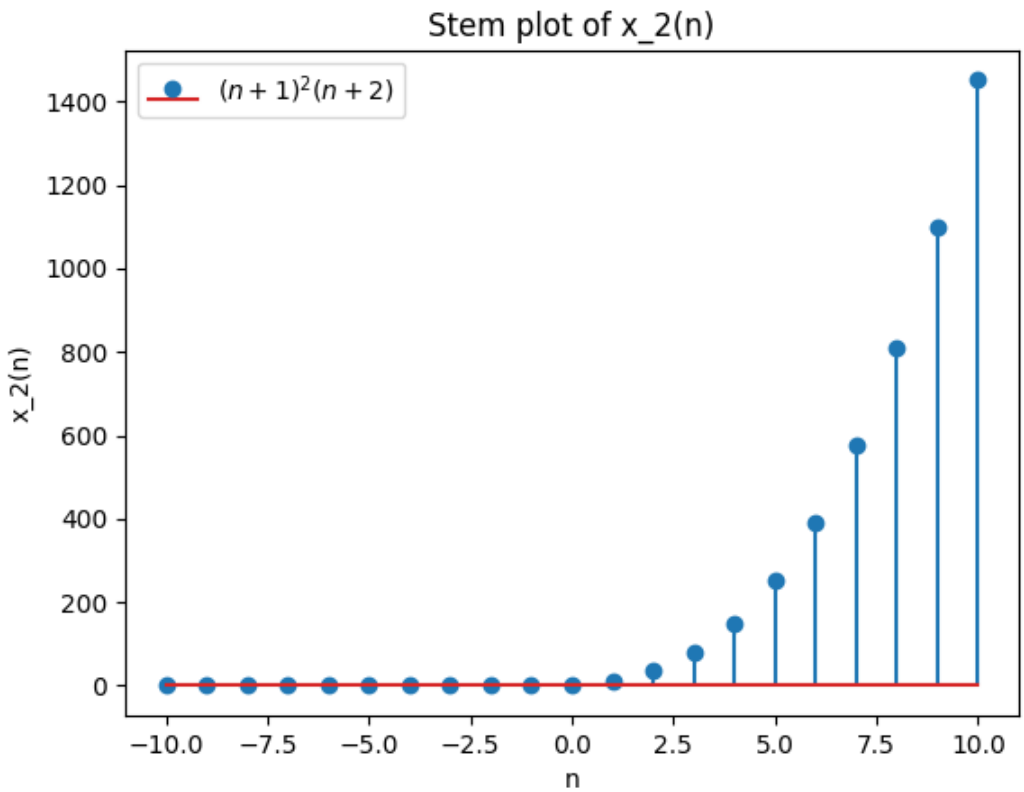

Figure 3.3: Stem Plot of $x_2(n)$

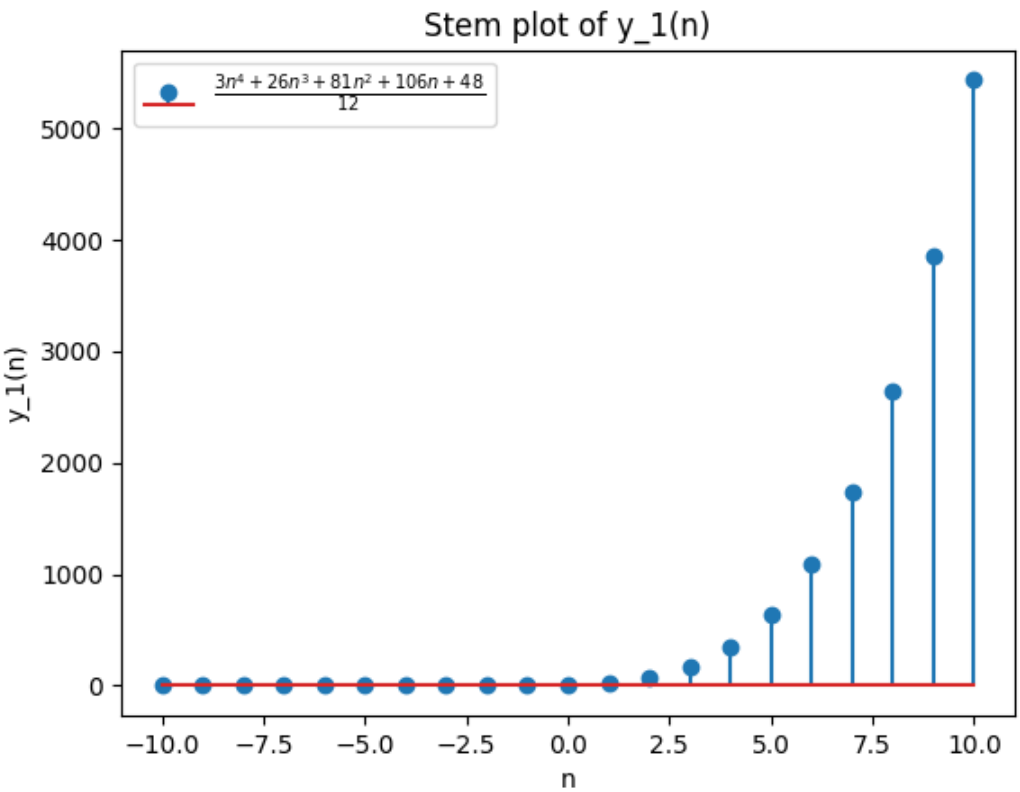

Figure 3.4: Stem Plot of $y_1(n)$

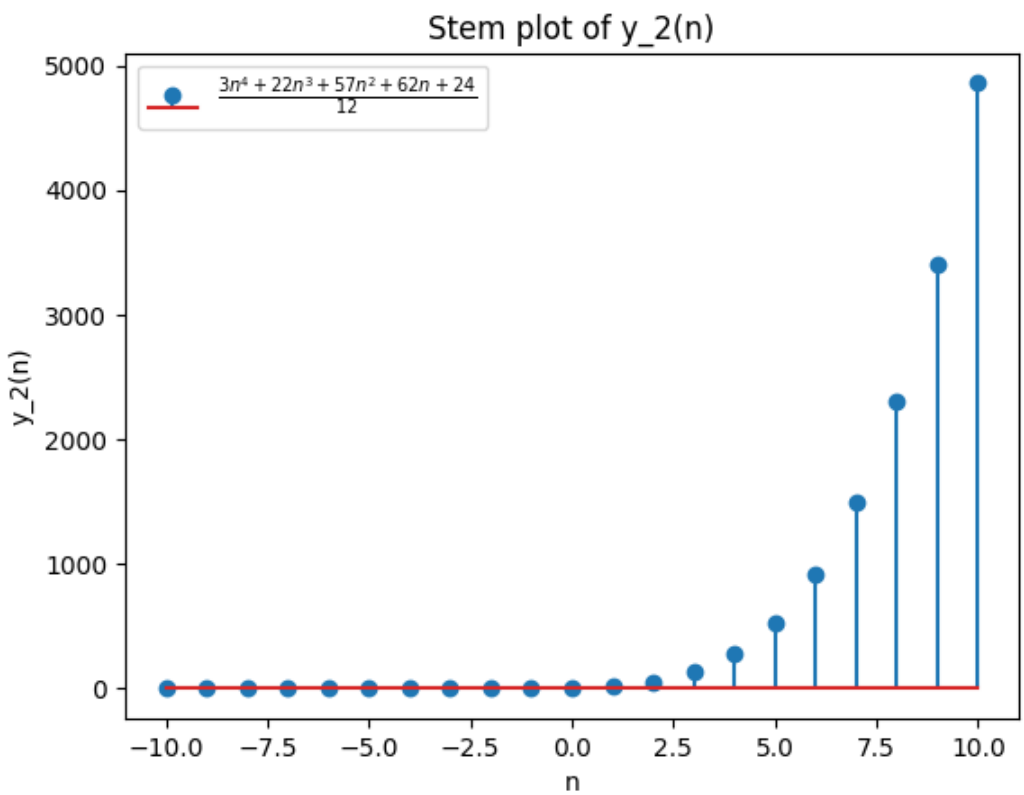

Figure 3.5: Stem Plot of $y_2(n)$

3.0.3 Write the five terms at n = 1, 2, 3, 4, 5 of the sequence and obtain the Z-transform of the series

$$x(n) = -1, \qquad n = 0 \tag{3.29}$$

$$= \frac{x(n-1)}{n}, \qquad n > 0 \tag{3.30}$$

$$= 0, \qquad n < 0 \tag{3.31}$$

Solution:

$$x(1) = \frac{x(0)}{1} = -1 \tag{3.32}$$

$$x(2) = \frac{x(1)}{2} = -\frac{1}{2} \tag{3.33}$$

$$x(3) = \frac{x(2)}{3} = -\frac{1}{(2)(3)} = -\frac{1}{6} \tag{3.34}$$

$$x(4) = \frac{x(3)}{4} = -\frac{1}{(2)(3)(4)} = -\frac{1}{24} \tag{3.35}$$

$$x(5) = \frac{x(4)}{5} = -\frac{1}{(2)(3)(4)(5)} = -\frac{1}{120} \tag{3.36}$$

$$x(n) = \frac{-1}{n!}(u(n)) \tag{3.37}$$

$$x(n) \overset{\mathcal{Z}}{\longleftrightarrow} X(z) \tag{3.38}$$

$$X(z) = \sum_{n=-\infty}^{\infty} x(n) z^{-n} \tag{3.39}$$

using (3.37),

$$= \sum_{n=-\infty}^{\infty} \frac{-1}{n!} u(n) z^{-n} \tag{3.40}$$

$$= \sum_{n=0}^{\infty} \frac{-1}{n!} z^{-n} \tag{3.41}$$

$$= -e^{z^{-1}} \qquad \{z \in \mathbb{C} : z \neq 0\} \tag{3.42}$$

Symbol	**Value**	**Description**
$x(n)$	$\frac{-1}{n!}$	general term of the series
$X(z)$	$-e^{z^{-1}}$	Z-transform of x(n)
$u(n)$		unit step function

Table 3.3: Parameters

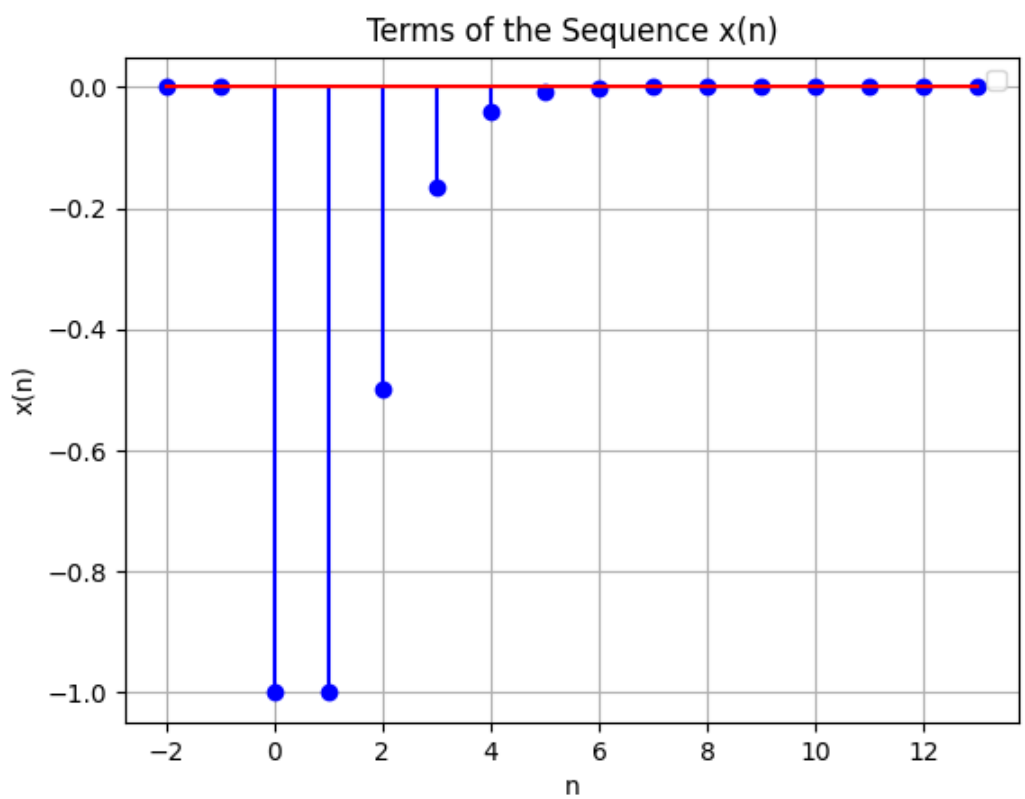

Figure 3.6: Plot of x(n) vs n

3.0.4 Subba Rao started work in 1995 at an annual salary of Rs. 5000 and received an increment of Rs. 200 each year. In which year did his income reach Rs. 7000?

Solution:

Parameter	Value	Description
$x(0)$	5000	Initial Income
d	200	Annual Increment (Common Difference)
$x(n)$	$(x(0) + nd)u(n)$	n^{th} term of the AP

Table 3.4: Input Parameters

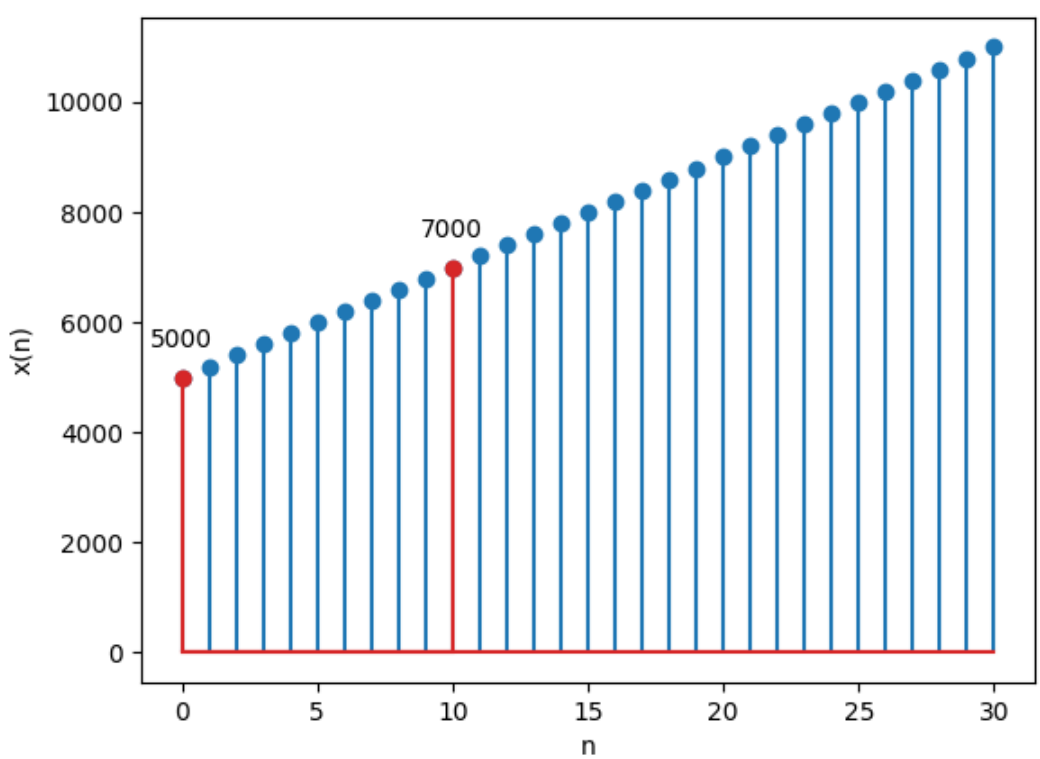

Figure 3.7: Plot of $x(n)$ vs n. See Table 3.4 for details.

From the values given in Table 3.4:

$$7000 = 5000 + 200n \tag{3.43}$$

$$\implies 2000 = 200n \tag{3.44}$$

$$\therefore n = 10 \tag{3.45}$$

Let Z-transform of $x(n)$ be $X(z)$.

$$X(z) = \frac{x(0)}{1 - z^{-1}} + \frac{dz^{-1}}{(1 - z^{-1})^2} \quad |z| > 1 \tag{3.46}$$

Using the values from Table 3.4:

$$X(z) = \frac{5000}{1 - z^{-1}} + \frac{200z^{-1}}{(1 - z^{-1})^2} \quad |z| > 1 \tag{3.47}$$

3.0.5 Consider the sequence whose n^{th} term is given by 2^n. Find the first 6 terms of this sequence.

Solution:

Variable	**Description**	**Value**
$x(n)$	general term of sequence	$2^n u(n)$

Table 3.5: input parameters

$$X(Z) = \frac{1}{1 - 2z^{-1}} \quad |z| > |2| \tag{3.48}$$

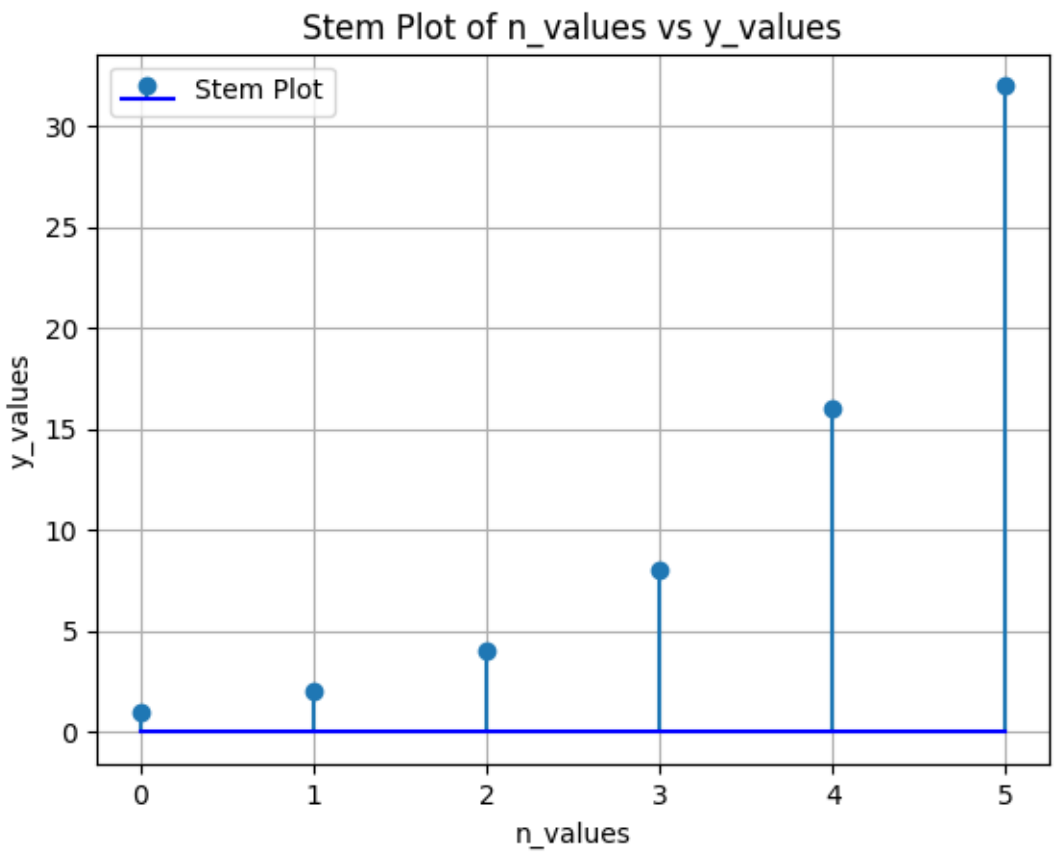

Figure 3.8: Six terms of given sequence

3.0.6 If the sum of first 7 terms of an AP is 49 and that of 17 terms is 289, find the sum of first n terms.

Solution:

Variable	Description
$x(0)$	First term of the AP
d	Common difference of the AP
$y(n)$	Sum of $n+1$ terms of the AP
$x(n)$	General term

Table 3.6: Variables Used

$$y(n) = \frac{n+1}{2}\left(2x(0) + nd\right) u(n) \tag{3.49}$$

$$y(6) = 49 \tag{3.50}$$

$$y(16) = 289 \tag{3.51}$$

Then,

$$x(0) + 3d = 7 \tag{3.52}$$

$$x(0) + 8d = 17 \tag{3.53}$$

From equations 3.52 and 3.53, the augmented matrix is:

$$\begin{pmatrix} 1 & 3 & 7 \\ 1 & 8 & 17 \end{pmatrix} \xleftrightarrow{R_2 \leftarrow R_2 - R_1} \begin{pmatrix} 1 & 3 & 7 \\ 0 & 5 & 10 \end{pmatrix} \tag{3.54}$$

$$\xleftrightarrow{R_1 \leftarrow R_1 - \frac{3}{5} R_2} \begin{pmatrix} 1 & 0 & 1 \\ 0 & 5 & 10 \end{pmatrix} \tag{3.55}$$

$$\xleftrightarrow{R_2 \leftarrow \frac{R_2}{5}} \begin{pmatrix} 1 & 0 & 1 \\ 0 & 1 & 2 \end{pmatrix} \tag{3.56}$$

$$\implies \begin{pmatrix} x(0) \\ d \end{pmatrix} = \begin{pmatrix} 1 \\ 2 \end{pmatrix} \tag{3.57}$$

$$x(n) = (1 + 2n)\, u(n) \tag{3.58}$$

$$X(z) = \frac{1}{1 - z^{-1}} + \frac{2z^{-1}}{(1 - z^{-1})^2} \quad \{z \in \mathbb{C} : |z| > 1\} \tag{3.59}$$

$$y(n) = x(n) * u(n) \tag{3.60}$$

$$Y(z) = X(z)\, U(z) \tag{3.61}$$

$$\implies Y(z) = \left(\frac{1}{1 - z^{-1}} + \frac{2z^{-1}}{(1 - z^{-1})^2} \right) \left(\frac{1}{1 - z^{-1}} \right) \tag{3.62}$$

$$= \frac{1}{(1 - z^{-1})^2} + \frac{2z^{-1}}{(1 - z^{-1})^3} \tag{3.63}$$

$$(n + 1)\, u(n) \xleftrightarrow{\mathcal{Z}} \frac{1}{(1 - z^{-1})^2} \{z \in \mathbb{C} : |z| > 1\} \tag{3.64}$$

$$n((n + 1)\, u(n)) \xleftrightarrow{\mathcal{Z}} \frac{2z^{-1}}{(1 - z^{-1})^3} \{z \in \mathbb{C} : |z| > 1\} \tag{3.65}$$

From equations (B.11.1) and (B.11.2), taking the inverse Z Transform,

$$y(n) = (n+1)\,u(n) + n\,((n+1)\,u(n)) \tag{3.66}$$

$$\implies y(n) = (n+1)^2\ u(n) \tag{3.67}$$

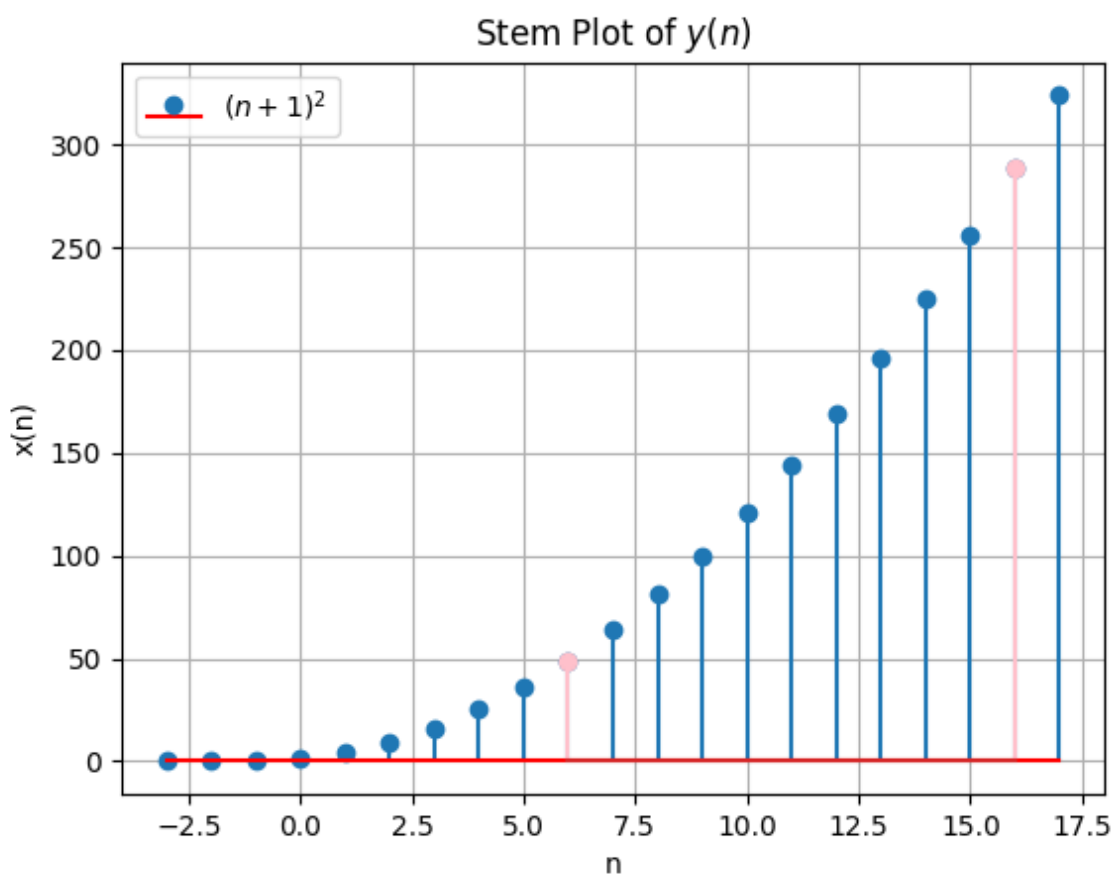

Figure 3.9: Stem Plot of y(n)

3.0.7 Write the first five terms of the sequence and obtain the corresponding series:

$a_1 = a_2 = 2$, $a_n = a_{n-1} - 1$, $n > 2$

Solution:

Parameter	**Description**	**Value**
$x(0)$	First term	2
$x(1)$	Second term	2
ROC	Region of convergence	$\left\{z : \left\lvert\sum_{n=-\infty}^{\infty} x(n)z^{-n}\right\rvert < \infty\right\}$
$x(n)$	General term	$x(n) = \begin{cases} ? & ; n \geq 0 \\ 0 & ; n < 0 \end{cases}$

Table 1: Parameter Table

$$x(n) - x(n-1) = 2u(n) - 2u(n-1) - u(n-2) \tag{3.68}$$

$$X(z) - z^{-1}X(z) = \frac{2}{(1-z^{-1})} - \frac{z^{-2}}{(1-z^{-1})} - \frac{2z^{-1}}{(1-z^{-1})} \tag{3.69}$$

$$X(z) = \frac{2 - 2z^{-1} - z^{-2}}{(1-z^{-1})^2}, |z| > 1 \tag{3.70}$$

Using partial fractions

$$X(z) = \frac{2z^{-1}}{(1-z^{-1})} - \frac{z^{-2}}{(1-z^{-1})^2} + 2 \tag{3.71}$$

Taking inverse Z-transform by result of equation (B.4.6) in equation (3.71):

$$x(n) = 2u(n) + (1-n)u(n-1) \tag{3.72}$$

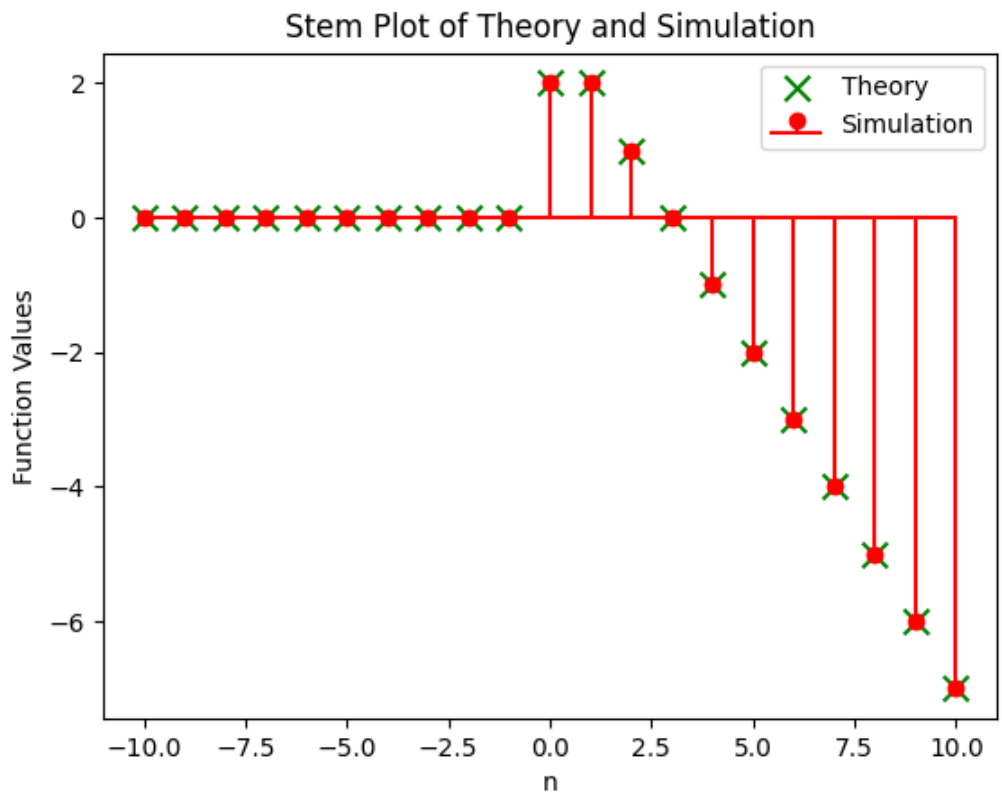

Figure 3.10: Comparison of Theory and Simulated Values

From the figureFig. 3.10 we can see that the theoretical and simulated values overlap.

3.0.8 Insert two numbers between 3 and 81 so that the resulting sequence is G.P.

Solution:

Parameter	**Description**	**Value**
$x(0)$	First term of G.P.	3
$x(3)$	Fourth term of G.P.	81
r	common ratio of G.P.	r

Table 3.8: input values

(a)

$$x(n) = x(0)\, r^n \tag{3.73}$$

from the values in Table 3.8

$$\frac{x(0)\, r^3}{x(0)} = 27 \tag{3.74}$$

$$r = 3 \tag{3.75}$$

$\therefore$ Required numbers are 9 and 27.

(b)

$$x(n) = 3^{n+1} u(n) \tag{3.76}$$

$$X(z) = \frac{3}{1 - 3z^{-1}} \quad |z| > 3 \tag{3.77}$$

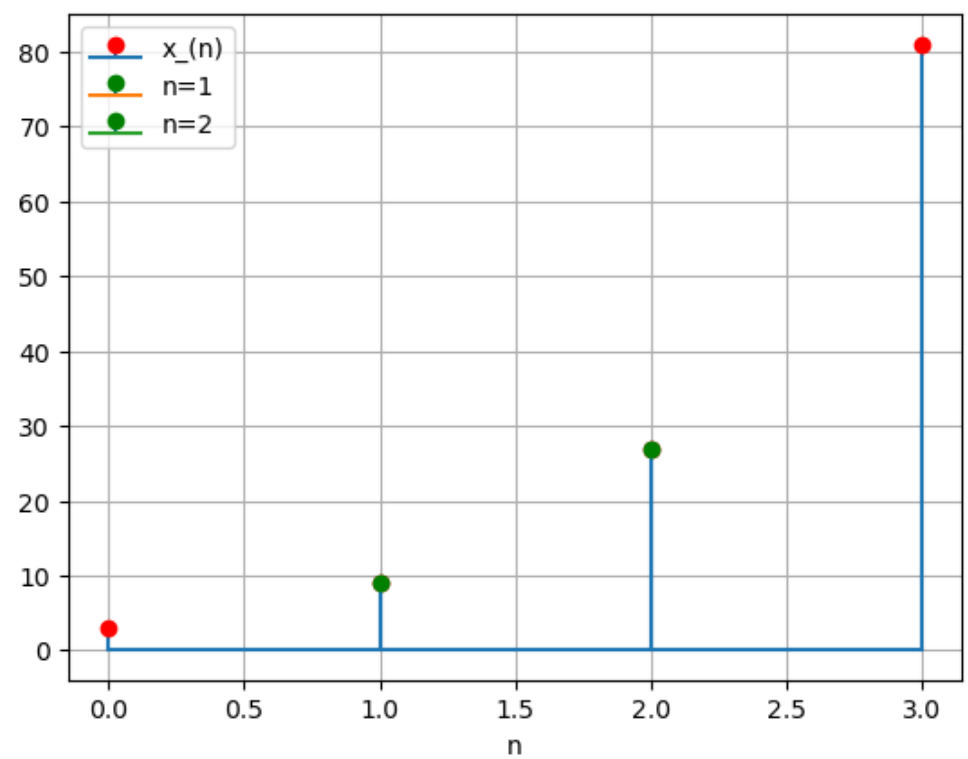

Figure 3.11: Graph of $x\,(n)$

3.0.9 What will Rs 500 amounts to in 10 years after its deposit in a bank which pays annual interest rate of 10% compounded annually?

Solution:

The Z-transform of a sequence $x(n)$ is given by:

$$x(n) = 500(1.1)^n u(n) \tag{3.78}$$

$$X(Z) = \frac{500}{1-(1.1)z^{-1}}; |z| > 1.1 \tag{3.79}$$

Parameter	Value	Description
$x(0)$	500	Principal amount before first year
r	1.1	Common ratio of GP
n	10	Number of years
$x(10)$	$500(1.1)^{10} = 1296.87$	Amount after 10 years

Table 3.9: Parameter Table

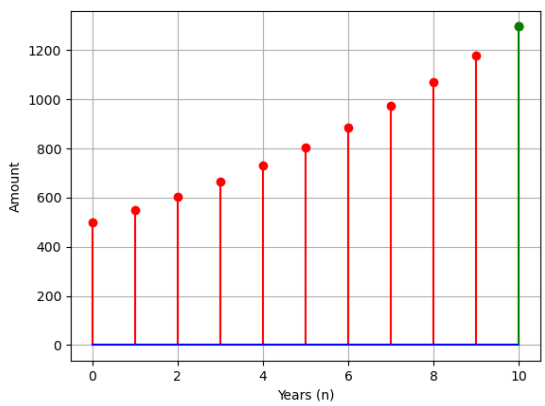

Figure 3.12: Plot of $x(n) = 500(1.1)^n$

3.0.10 Find the 20th term from the last term of the AP: $3, 8, 13.....253$.

Solution: As the 20th term is considered from last,

Parameter	Description	Value
$x(0)$	first term	253
d	common difference	$3 - 8 = -5$
$x(n)$	$(n+1)^{th}$ term	$(x(0) + nd)u(n)$
$u(n)$	unit step function	
$x(n)$	20th term	158

Table 3.10: Input table

From equation (B.1.1) and (B.3.2):

$$X(z) = \frac{253}{1 - z^{-1}} + \frac{-5z^{-1}}{(1 - z^{-1})^2}; \{|z| > 1\} \tag{3.80}$$

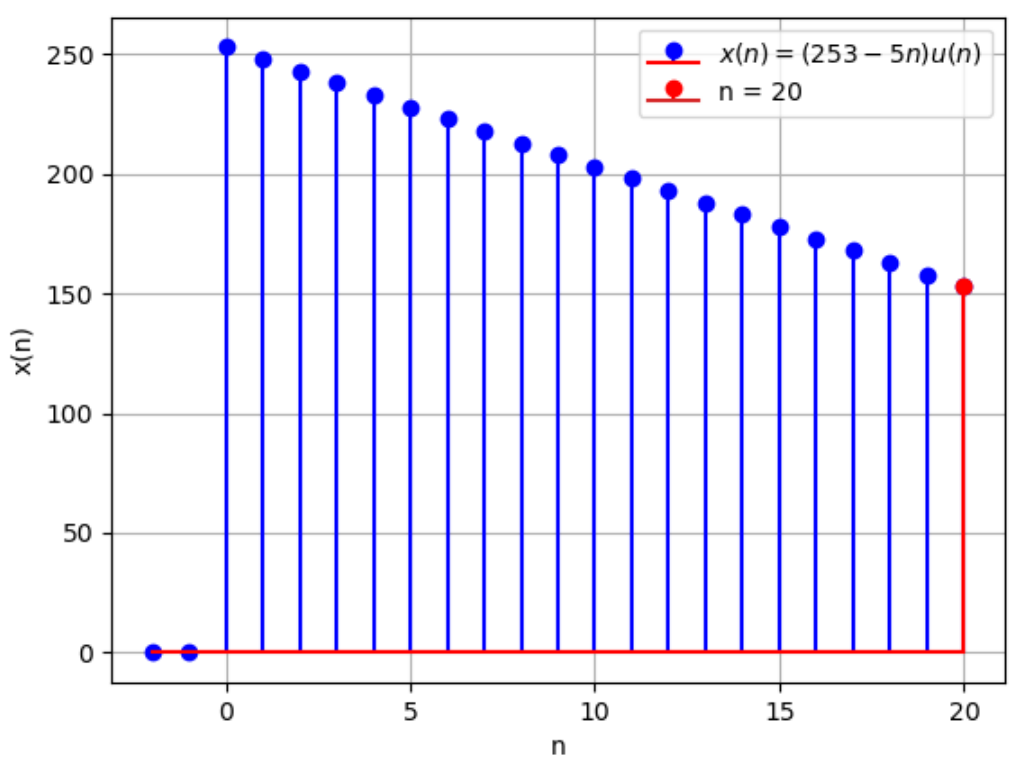

Figure 3.13:

3.0.11 Find the sum to n terms of series , whose n^{th} term is : $n(n+1)(n+4)$.

Solution:

Parameter	**Description**	**Value**
$x(n)$	n^{th} term of series	$n(n+1)(n+4)u(n)$
$y(n)$	sum of n terms of series	

Table 3.11: Given parameters

$$nu(n) \overset{\mathcal{Z}}{\longleftrightarrow} \frac{z^{-1}}{\left(1-z^{-1}\right)^2} \{|z|>1\} \tag{3.81}$$

$$n^2u(n) \overset{\mathcal{Z}}{\longleftrightarrow} \frac{z^{-1}\left(1+z^{-1}\right)}{\left(1-z^{-1}\right)^3} \{|z|>1\} \tag{3.82}$$

$$n^3u(n) \overset{\mathcal{Z}}{\longleftrightarrow} \frac{z^{-1}\left(1+4z^{-1}+z^{-2}\right)}{\left(1-z^{-1}\right)^4} \{|z|>1\} \tag{3.83}$$

$$n^4u(n) \overset{\mathcal{Z}}{\longleftrightarrow} \frac{z^{-1}\left(1+11z^{-1}+11z^{-2}+z^{-3}\right)}{\left(1-z^{-1}\right)^5} \{|z|>1\} \tag{3.84}$$

From equation (B.3.2) to (B.3.4),

$$X(z) = \frac{z^{-1}\left(1+4z^{-1}+z^{-2}\right)}{\left(1-z^{-1}\right)^4} + \frac{5z^{-1}\left(z^{-1}+1\right)}{\left(1-z^{-1}\right)^3} + \frac{4z^{-1}}{\left(1-z^{-1}\right)^2} \{|z|>1\} \tag{3.85}$$

$$Y(z) = X(z)U(z) \tag{3.86}$$

$$= \frac{z^{-1}\left(1+4z^{-1}+z^{-2}\right)}{\left(1-z^{-1}\right)^5} + \frac{5z^{-1}\left(z^{-1}+1\right)}{\left(1-z^{-1}\right)^4} + \frac{4z^{-1}}{\left(1-z^{-1}\right)^3} \tag{3.87}$$

$$= \frac{1}{4}\left[\frac{z^{-1}\left(1+11z^{-1}+11z^{-2}+z^{-3}\right)}{\left(1-z^{-1}\right)^{5}}\right] + \frac{13}{6}\left[\frac{z^{-1}\left(1+4z^{-1}+z^{-2}\right)}{\left(1-z^{-1}\right)^{4}}\right] + \frac{19}{4}\left[\frac{z^{-1}\left(1+z^{-1}\right)}{\left(1-z^{-1}\right)^{3}}\right] + \frac{17}{6}\left[\frac{z^{-1}}{\left(1-z^{-1}\right)^{2}}\right]\{|z|>1\} \quad (3.88)$$

Taking reverse z transform, using equations (3.81) to (3.84)

$$y(n) = \left(\frac{n^4}{4}+\frac{13n^3}{6}+\frac{19n^2}{4}+\frac{17n}{6}\right)u\left(n\right) \quad (3.89)$$

$$= \left(\frac{n^4}{4}+\frac{2n^3}{4}+\frac{10n^3}{6}+\frac{n^2}{4}+\frac{15n^2}{6}+\frac{4n^2}{2}+\frac{5n}{6}+\frac{4n}{2}\right)u\left(n\right) \quad (3.90)$$

$$= \left(\frac{n^4+2n^3+n^4}{4}\right)u\left(n\right)+\left(\frac{10n^3+15n^2+5n}{6}\right)u\left(n\right) + \left(\frac{4n^2+4n}{2}\right)u\left(n\right) \quad (3.91)$$

$$= \left(\frac{n^2\left(n+1\right)^2}{4}+\frac{5n(n+1)(2n+1)}{6}+\frac{4n(n+1)}{2}\right)u\left(n\right) \quad (3.92)$$

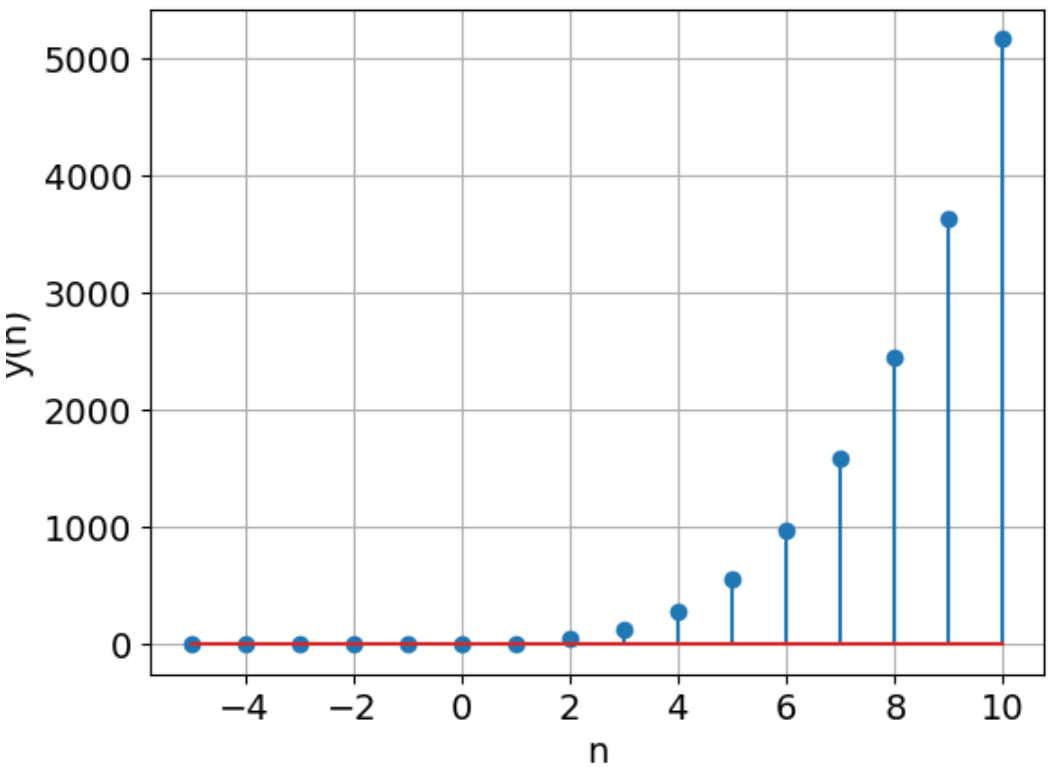

Figure 3.14: Sum of n terms of series

3.0.

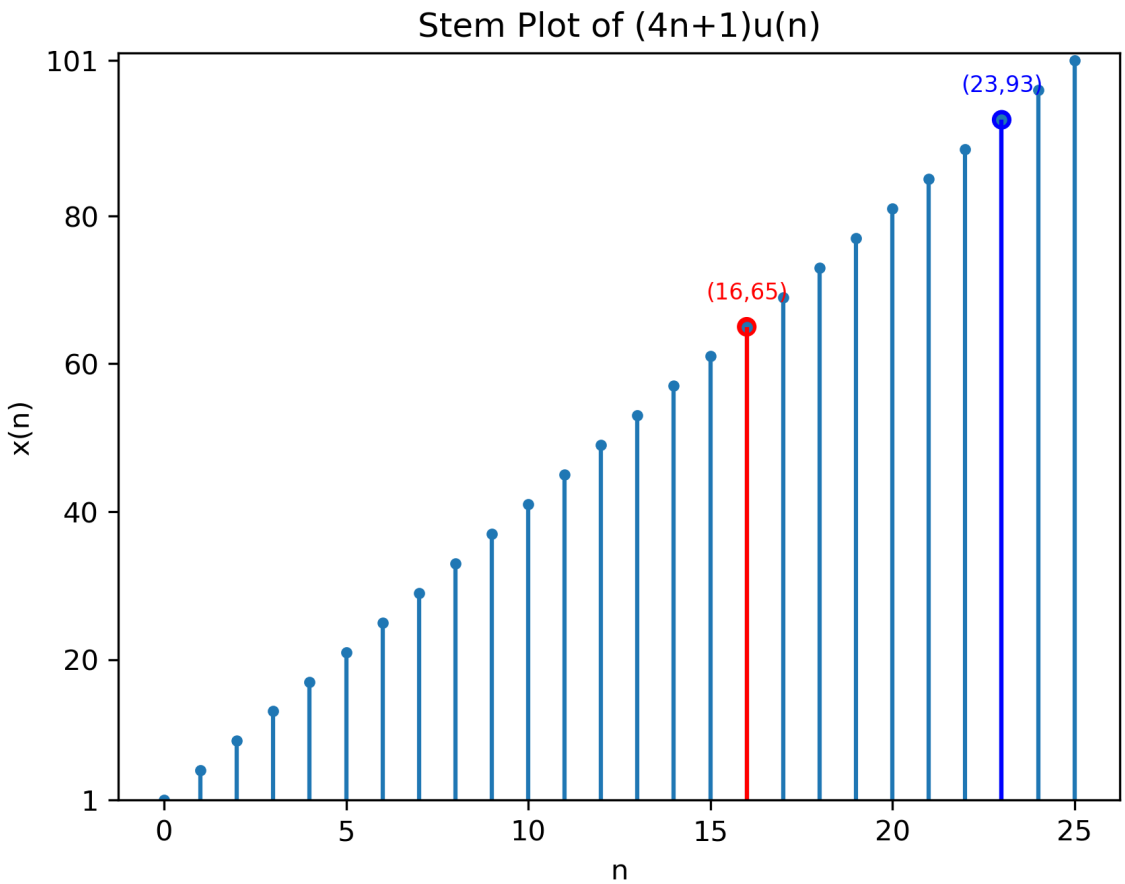

Figure 3.15: $x(n)$ vs n

12 Find the indicated terms in the sequence whose nth terms is $a(n) = 4n - 3$. Find $a(17)$ and $a(24)$.

Solution: In the question, following information is provided:

$$x(n) = (4n + 1)(u(n)) \tag{3.93}$$

Symbol	Value	Description
$x(n)$	$(4n+1)u(n)$	The nth term of the sequence
$x(16)$	?	17th term
$x(23)$	?	24th term

Table 3.12: Parameters

$$x(16) = 4 \times 16 + 1 = 65 \tag{3.94}$$

$$x(23) = 4 \times 23 + 1 = 93 \tag{3.95}$$

Using Z-Transform,

$$X(z) = 4\frac{z^{-1}}{(1-z^{-1})^2} + \frac{1}{1-z^{-1}} \quad |z| > 1 \tag{3.96}$$

3.0.

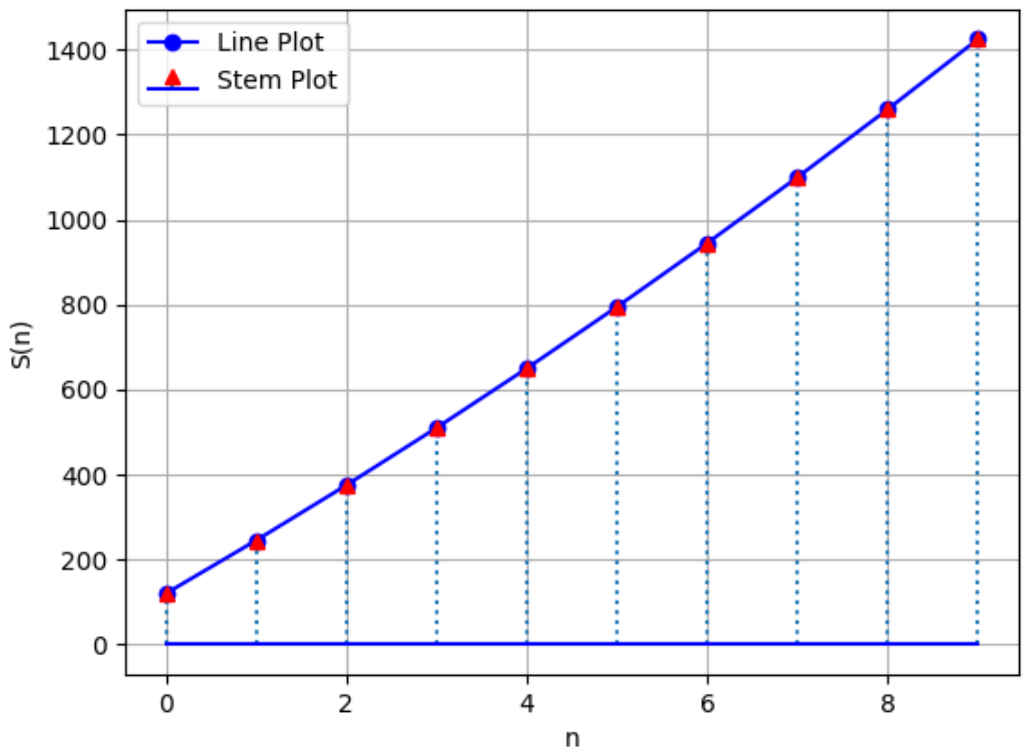

Figure 3.16: Plot of the sum of n terms taken from Python

13 The difference between any two cosecutive interior angles of a polygon is 5°.If the smallest angle is 120°,find the number of sides of polygon.

Solution:

Variable	**Description**	**Value**
$x(0)$	first term of AP	120
d	common difference of AP	5
$x(n)$	general term of AP	none

Table 3.13: input parameters

Sum of interior angles of a polygon with $n+1$ sides is given by

$$S = (n-1)180 \tag{3.97}$$

Sum of n terms of AP is given by

$$y(n) = x(n) * u(n) \tag{3.98}$$

where $x(n) = 120 + 5n$

$$x(n) * u(n) = (n-1)180 \tag{3.99}$$

$$Y(z) = X(z)U(z) \tag{3.100}$$

$$= \left(\frac{x(0)}{1-z^{-1}} + \frac{dz^{-1}}{(1-z^{-1})^2}\right)\frac{1}{1-z^{-1}} \quad |z| > 1 \tag{3.101}$$

$$= \frac{120}{(1-z^{-1})^2} + \frac{5z^{-1}}{(1-z^{-1})^3} \quad |z| > 1 \tag{3.102}$$

$$(n+1)\,u\,(n) \overset{\mathcal{Z}}{\longleftrightarrow} \left(\frac{1}{(1-z^{-1})^2}\right) \quad |z| > 1 \tag{3.103}$$

$$\frac{(n)\,(n-1)}{2} u\,(n-1) \overset{\mathcal{Z}}{\longleftrightarrow} \left(\frac{z^{-1}}{(1-z^{-1})^3}\right) \quad |z| > 1 \tag{3.104}$$

applying inverse Z-transform for each term and solving we get,

$$y\,(n) = \frac{n+1}{2}\,(240+5n)\,u(n) \tag{3.105}$$

now from (3.99)

$$y(n) = (n-1)180 \tag{3.106}$$

$$\frac{n+1}{2}\,(240+5n)\,u(n) = (n-1)180 \tag{3.107}$$

now replace n by $n-1$:

$$n(235+5n) = (n-2)360 \tag{3.108}$$

$$5n^2 - 125n + 720 = 0 \tag{3.109}$$

$$n = 16, 9 \tag{3.110}$$

3.0.

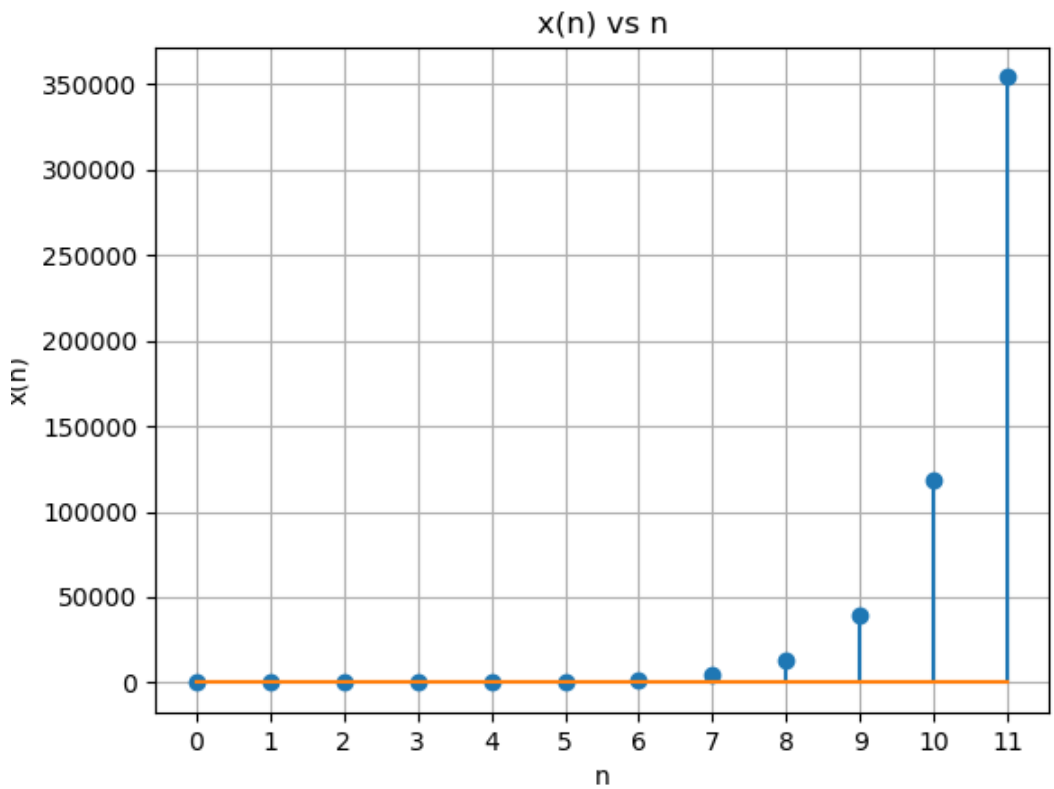

Figure 3.17: plot x(n)vs n $p = 486,\ \ q = 13122,\ \ s = 354294,\ \ r = 3$

14 The 5th,8th and 11th terms of a GP are p,q and s respectively .show that $q^2 = ps$

Solution:

Symbol	**Value**	**Description**
$x(5)$	p	$x(0)\,r^5$
$x(8)$	q	$x(0)\,r^8$
$x(11)$	s	$x(0)\,r^{11}$
$x(n)$		$x(0)\,r^n u(n)$
r	$\left(\frac{s}{p}\right)^{\frac{1}{6}}$	common ratio

Table 3.14: input parameters

From Table 3.14:

$$q^2 = x\left(0\right)\ r^8\, x\left(0\right)\ r^8 \tag{3.111}$$

$$= x\left(0\right)^2\ r^{16} \tag{3.112}$$

$$ps = x\left(0\right)\ r^5\, x(0)\, r^{11} \tag{3.113}$$

$$= x\left(0\right)^2\ r^{16} \tag{3.114}$$

$$\implies q^2 = ps \tag{3.115}$$

now we will find r and x(0):

$$\frac{s}{p} = \frac{x\left(0\right) r^{11}}{x\left(0\right) r^5} \tag{3.116}$$

$$r = \left(\frac{s}{p}\right)^{\frac{1}{6}} \tag{3.117}$$

$$p = x\left(0\right)\left(\frac{s}{p}\right)^{\frac{5}{6}} \tag{3.118}$$

$$x\left(0\right) = \frac{p^{\frac{11}{6}}}{s^{\frac{5}{6}}} \tag{3.119}$$

Applying z-Transform:

$$X(z) = \frac{x\left(0\right)}{1 - r\, z^{-1}}\ \ , |z| > |r| \tag{3.120}$$

$$\implies X(z) = \frac{p^3}{p^{\frac{7}{6}} s^{\frac{5}{6}} - q^2 z^{-1}}\ , |z| > \left|\left(\frac{q}{p}\right)^{\frac{1}{3}}\right| \tag{3.121}$$

3.0.

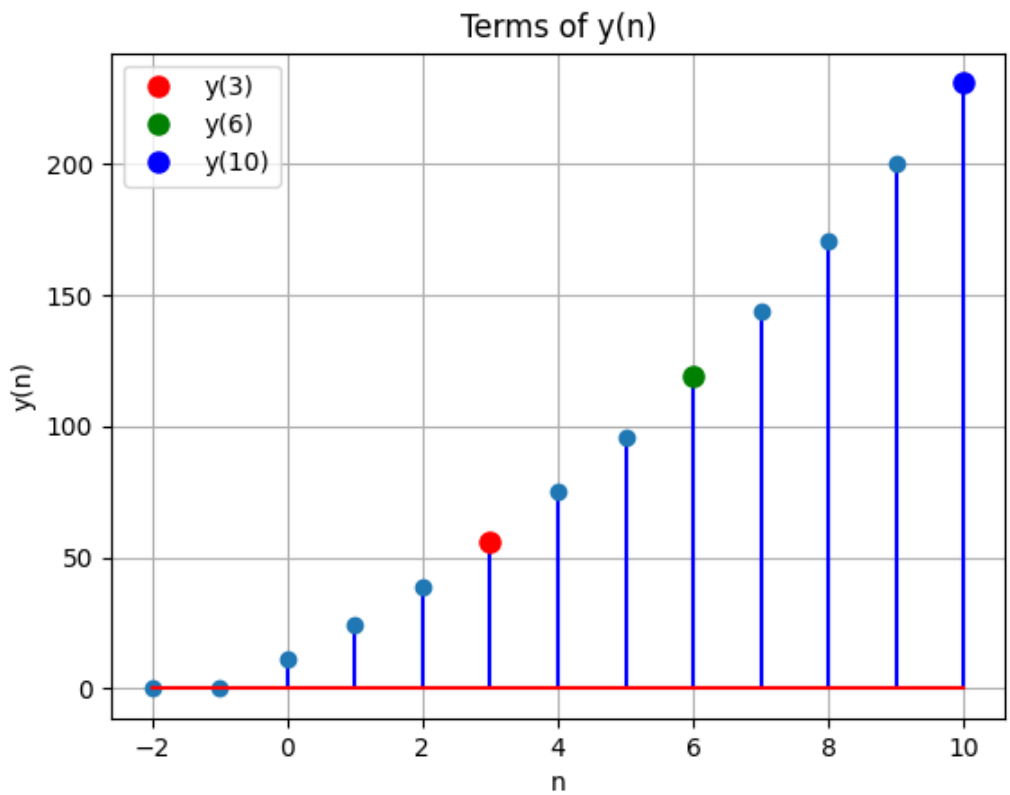

Figure 3.18: Plot y(n) vs n

15 The sum of the first four terms of an A.P. is 56. The sum of the last four terms is 112. If its first term is 11, then find the number of terms.

Solution:

$$y\left(n\right) = \left[\frac{\left(n+1\right)}{2}\left(2x\left(0\right)+nd\right)\right]u\left(n\right) \tag{3.122}$$

$$\implies y(3) = \frac{4}{2}\left(2x\left(0\right)+3d\right) \tag{3.123}$$

$$\tag{3.124}$$

Symbol	Value	Description
$x(0)$	11	First term of AP
$y\left(3\right)$	56	Sum of the first four terms of AP
$y\left(n\right)-y\left(n-4\right)$	112	Sum of the last four terms of AP

Table 3.15: Input Parameters

From Table 3.15:

$$\frac{4}{2}\left(2x\left(0\right)+3d\right)=56 \tag{3.125}$$

$$2x\left(0\right)+3d=28 \tag{3.126}$$

$$\implies d=2 \tag{3.127}$$

$$y\left(n\right)-y\left(n-4\right)=\frac{4}{2}\left(2x\left(n\right)+3\left(-d\right)\right) \tag{3.128}$$

From Table 3.15:

$$\frac{4}{2}\left(2x\left(n\right)+3\left(-d\right)\right)=112 \tag{3.129}$$

$$2x\left(n\right)-3d=56 \tag{3.130}$$

$$\implies x\left(n\right)=31 \tag{3.131}$$

$$x\left(0\right)+\left(n\right)2=31 \tag{3.132}$$

$$\implies n=10 \tag{3.133}$$

$$x\left(n\right)=\left(x\left(0\right)+2n\right)u\left(n\right) \tag{3.134}$$

$$\implies X\left(z\right)=\frac{x\left(0\right)}{1-z^{-1}}+2\frac{z^{-1}}{\left(1-z^{-1}\right)^{2}}. \quad \left|z\right|>1 \tag{3.135}$$

3.0.16 Find the sum to n terms of the series whose n^{th} term is given by $(2n-1)^2$? **Solution:**

3.0.17 If the 4th, 10th and 16th terms of a G.P. are x, y, and z, respectively. Prove that $x,\ y,\ z$ are in G.P.

Solution:

Symbol	**Value**	**Description**
x	$x(0)\,r^4$	$x(4)$
y	$x(0)\,r^{10}$	$x(10)$
z	$x(0)\,r^{16}$	$x(16)$
r	?	$\frac{x(n)}{x(n-1)}$
$x(0)$	?	First term
$x(n)$	$x(0)\,r^n u(n)$	General Term

Table 3.16: **Given Information**

(a) From Table 3.0.17,

$$x = x(3) = x(0)\,r^3 \tag{3.136}$$

$$y = x(9) = x(0)\,r^9 \tag{3.137}$$

$$z = x(15) = x(0)\,r^{15} \tag{3.138}$$

Consider $\frac{x(9)}{x(3)}$ and $\frac{x(15)}{x(9)}$;

$$\frac{x(9)}{x(3)} = \frac{x(0)\,r^9}{x(0)\,r^3} = r^6 = \frac{x(15)}{x(9)} = \frac{x(0)\,r^{15}}{x(0)\,r^9} \tag{3.139}$$

From (3.139), $x(3)$, $x(9)$, $x(15)$ are in G.P.

$\therefore x,\ y,\ z$ are in G.P.

(b) $x(0)$ and r can be expressed in terms of x, y, and z in the following manner.

$$\frac{y}{x} = r^6 \tag{3.140}$$

$$\implies r = \sqrt[6]{\frac{y}{x}} = \left(\frac{y}{x}\right)^{\frac{1}{6}} \tag{3.141}$$

$$\implies x(0) = \frac{x}{r^3} = x\left(\frac{x}{y}\right)^{\frac{3}{6}} \tag{3.142}$$

$$\therefore\ x(0) = x^{\frac{5}{3}} y^{-\frac{2}{3}} \text{ and } r = \left(\frac{y}{x}\right)^{\frac{1}{6}} = y^{\frac{1}{6}} x^{-\frac{1}{6}} \tag{3.143}$$

(c) From (B.5.4) Z-transform of a G.P. is

$$X(z) = \frac{x(0)}{1 - rz^{-1}}; |z| > |r| \tag{3.144}$$

Substituting r and $x(0)$ from (3.143),

$$X(z) = \frac{x^{\frac{5}{3}} y^{-\frac{2}{3}}}{1 - \left(\frac{y}{x}\right)^{\frac{1}{6}} z^{-1}} \tag{3.145}$$

(d)

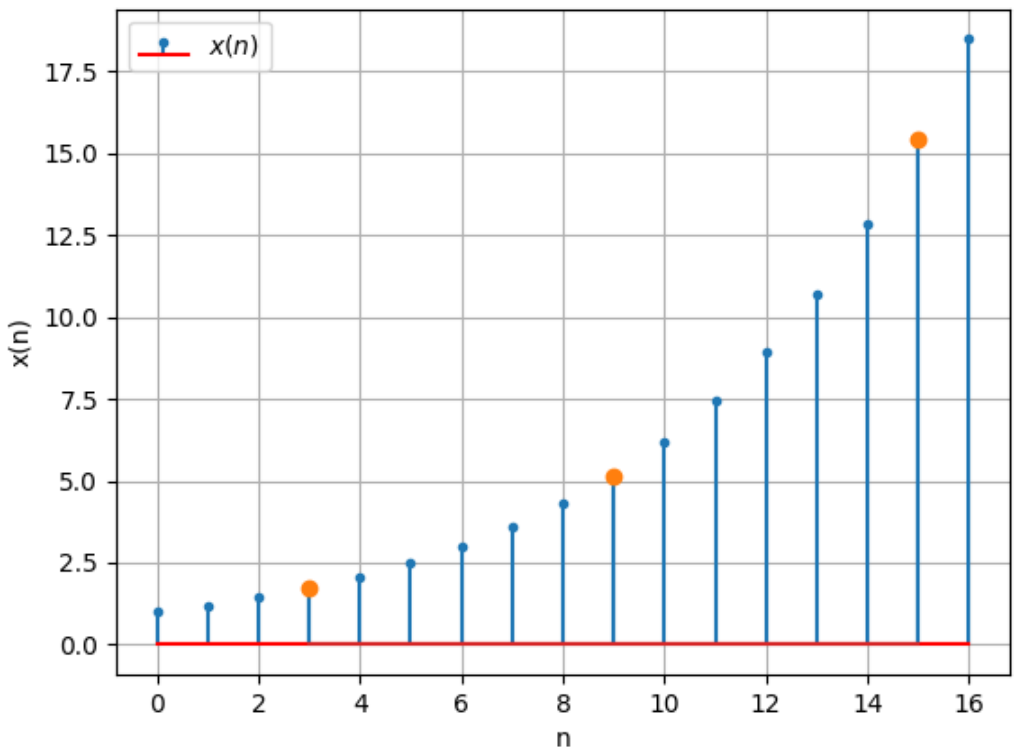

Figure 3.19: Stem Plot of $x(n)$ vs n

Example Let $x(0) = 1$ and $r = 1.2$

$$x = x(3) = (1.2)^3 \tag{3.146}$$

$$y = x(9) = = (1.2)^9 \tag{3.147}$$

$$z = x(15) = (1.2)^{15} \tag{3.148}$$

3.0.18 Show that the ratio of the sum of the first n terms of a geometric progression (G.P.) to the sum of terms from $(n+1)$th to $(2n)$th term is $\frac{1}{r^n}$. **Solution:**

3.0.19 A G.P consists of an even number of terms. If the sum of all terms is 5 times the sum of terms occupying odd places, then find its common ratio.

Solution: Solving the Question in time domain:

Parameter	Description	condition
N	Number of terms in the G.P	-
M	number of odd place terms	N=2M
$x(0)$	first term in the G.P	-
r	common ratio in the G.P	-
$x(n)$	$n+1$ th term in the G.P	$x(n) = x(0)r^n$
$y(n)$	sum of G.P series	$y(n) = x(0)\left(\frac{r^{n+1}-1}{r-1}\right)u(n)$
$x_o(n)$	$n+1$ th term of G.P of odd places	$x_o(n) = x(0)r^{2n}$
$y_o(n)$	sum of terms in odd places	$y_o(n) = x(0)\left(\frac{r^{n+1}-1}{r^2-1}\right)u(n)$

Table 3.17: Input Parameters

$$x(n) = x(0)r^n \tag{3.149}$$

$$y(n) = x(0)\left(\frac{r^{n+1}-1}{r-1}\right)u(n) \tag{3.150}$$

The sum of terms in odd places:

$$x_o(n) = x(0)r^{2n} \tag{3.151}$$

$$y_o(n) = x(0)\left(\frac{r^{n+1}-1}{r^2-1}\right)u(n) \tag{3.152}$$

Then from (3.150) and (3.152)

$$x(0)\left(\frac{r^N-1}{r-1}\right)u(n) = 5\left(x(0)\left(\frac{r^{2M}-1}{r^2-1}\right)u(n)\right) \tag{3.153}$$

$$\frac{r^2-1}{r-1} = 5 \tag{3.154}$$

$$\text{as } r \neq 1, \quad \text{hence } r = 4 \tag{3.155}$$

$$\tag{3.156}$$

X,Y,Xo,Yo are frequency counterparts of the above GP

$$X(z) = \frac{x(0)}{1 - rz^{-1}} \quad |z| > |r| \tag{3.157}$$

$$X_o(z) = \frac{x(0)}{1 - r^2 z^{-1}} \tag{3.158}$$

$$Y(z) = \frac{x(0)}{(1 - rz^{-1})(1 - z^{-1})} \tag{3.159}$$

$$Y_o(z) = \frac{x(0)}{\left(1 - rz^{\frac{-1}{2}}\right)(1 - z^{-1})} \tag{3.160}$$

3.0.20 Find the sum to indicated number of terms in the geometric progression $x^3, x^5, x^7, ...n$ terms (if $x \neq \pm 1$).

Solution:

Input Parameters	**Values**	**Description**
$x(0)$	x^3	Initial term
r	x^2	Common ratio
$x(n)$	$x^{2n+3}u(n)$	General term

Table 3.18: Given inputs

From Table 3.18,

$$X(z) = \frac{x(0)}{1 - rz^{-1}} \tag{3.161}$$

$$= \frac{x^3}{1 - x^2 z^{-1}} \quad |z| > x^2 \tag{3.162}$$

$$y(n) = x(n) * u(n) \tag{3.163}$$

$$Y(z) = X(z)U(z) \tag{3.164}$$

$$= \frac{x^3}{(1 - x^2 z^{-1})(1 - z^{-1})} \quad |z| > x^2 \cap |z| > 1 \tag{3.165}$$

$$= \frac{x^3}{x^2 - 1}\left(\frac{x^2}{1 - x^2 z^{-1}} - \frac{1}{1 - z^{-1}}\right) \tag{3.166}$$

$$u(n) \overset{\mathcal{Z}}{\longleftrightarrow} \frac{1}{1 - z^{-1}} \quad |z| > 1 \tag{3.167}$$

$$x^{2n+2}u(n) \overset{\mathcal{Z}}{\longleftrightarrow} \frac{x^2}{1 - x^2 z^{-1}} \quad |z| > x^2 \tag{3.168}$$

Taking inverse Z transform of $Y(z)$,

$$y(n) = x^3\left(\frac{x^{2n+2} - 1}{x^2 - 1}\right)u(n) \tag{3.169}$$

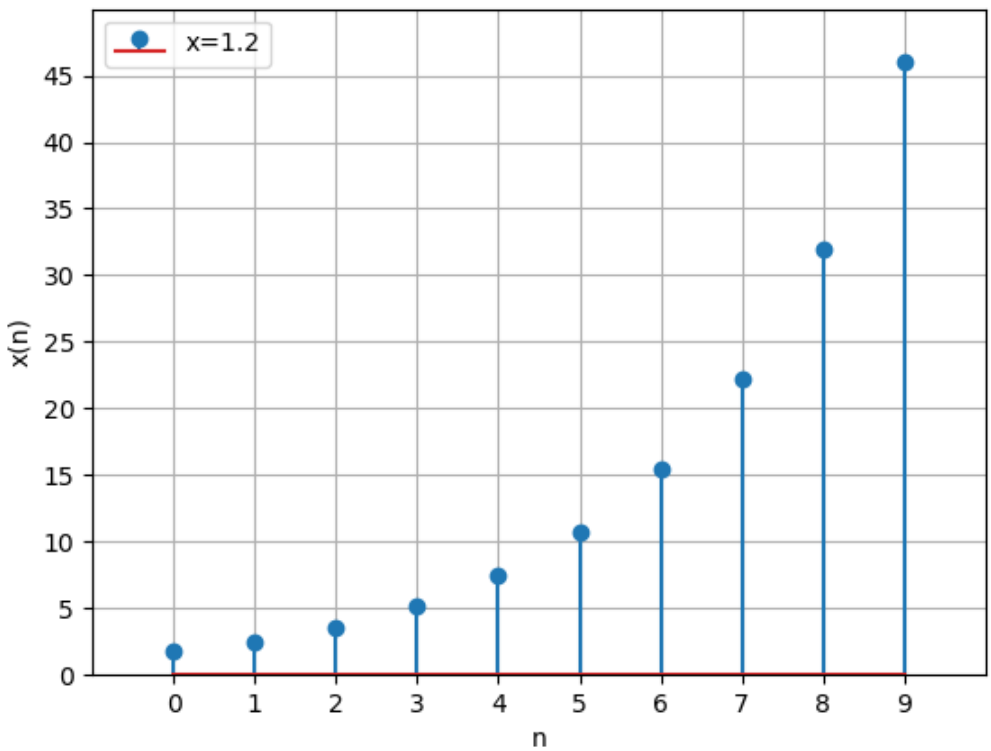

Figure 3.20: Plot of $x(n)$ for $x = 1.2$

3.0.21 Determine the AP whose third term is 16 and the 7th term exceeds the 5th term by 12.

Solution:

Parameter	**Value**	**Description**
$x(6) - x(4)$	12	7th term exceeds 5th by 12
$x(2)$	16	Third term
d	?	Common difference
$x(0)$	?	First term of AP
$x(n)$	$(x(0) + nd)u(n)$	General term

Table 3.19: Input parameters table

From Table 3.19

$$x(0) + 6d - x(0) - 4d = 12 \tag{3.170}$$

$$\implies 2d = 12 \tag{3.171}$$

$$\implies d = 6 \tag{3.172}$$

Also,

$$x(0) + 2d = 16 \tag{3.173}$$

$$\implies x(0) + 2(6) = 16 \tag{3.174}$$

$$\implies x(0) = 4 \tag{3.175}$$

$$\therefore x(n) = 6n + 4 \tag{3.176}$$

From Table 3.19

$$X(z) = x(0)\frac{1}{1 - z^{-1}} + d\frac{z^{-1}}{(1 - z^{-1})^2} \tag{3.177}$$

$$= 4\frac{1}{1 - z^{-1}} + 6\frac{z^{-1}}{(1 - z^{-1})^2} \tag{3.178}$$

$$= \frac{4 + 2z^{-1}}{(1 - z^{-1})^2} \quad |z| > 1 \tag{3.179}$$

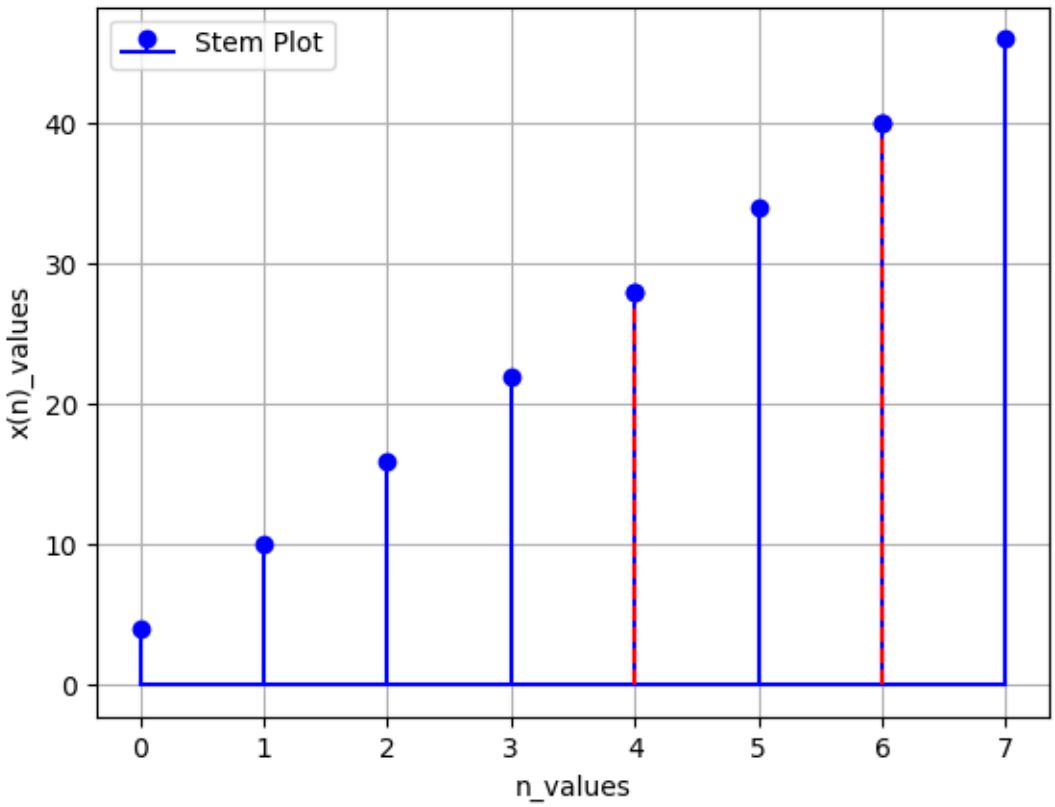

Figure 3.21: Given AP

3.0.22 Find the seventh term of the sequence where the nth term is given by $a_n = \frac{n^2}{2^n}$

Solution:

$$x(n) = \frac{(n+1)^2}{2^{(n+1)}}u(n) \tag{3.180}$$

Parameter	**Value**
$x(n)$	$\frac{(n+1)^2}{2^(n+1)}u(n)$
$x(6)$	?

Table 3.20: Input Parameters

$$x(6) = \frac{(6+1)^2}{2^{(6+1)}} \tag{3.181}$$

$$= \frac{49}{128} \tag{3.182}$$

(a) Scaling property:

$$a^n u(n) \overset{\mathcal{Z}}{\leftrightarrow} \frac{1}{(1-az^{-1})}, \quad |z| > |a| \tag{3.183}$$

(b) Differentiation property:

$$nu(n) \overset{\mathcal{Z}}{\leftrightarrow} (-z)\frac{dY(z)}{dz} \tag{3.184}$$

$$\implies nu(n) \overset{\mathcal{Z}}{\leftrightarrow} \frac{z^{-1}}{(1-z^{-1})^2}, \quad |z| > 1 \tag{3.185}$$

$$\implies n^2u(n) \overset{\mathcal{Z}}{\leftrightarrow} \frac{z^{-1}(1+z^{-1})}{(1-z^{-1})^3}, \quad |z| > 1 \tag{3.186}$$

(c) Time shifting property:

$$y(n-k) \overset{\mathcal{Z}}{\longleftrightarrow} z^{-k}Y(z) \tag{3.187}$$

The Z transform of $x(n)$ is given by:

from(4)

$$\frac{u(n)}{2^n} \overset{\mathcal{Z}}{\longleftrightarrow} \frac{1}{(1-(2z)^{-1})}, \quad |z| > \frac{1}{2} \tag{3.188}$$

from(5)

$$\frac{n}{2^n}u(n) \overset{\mathcal{Z}}{\longleftrightarrow} \frac{(2z)^{-1}}{(1-(2z)^{-1})^2}, \quad |z| > \frac{1}{2} \tag{3.189}$$

$$\frac{n^2}{2^n}u(n) \overset{\mathcal{Z}}{\longleftrightarrow} \frac{(2z)^{-1}(1+(2z)^{-1})}{(1-(2z)^{-1})^3}, \quad |z| > \frac{1}{2} \tag{3.190}$$

from(8)

$$\frac{(n+1)^2}{2^(n+1)}u(n) \overset{\mathcal{Z}}{\longleftrightarrow} (z)\frac{(2z)^{-1}(1+(2z)^{-1})}{(1-(2z)^{-1})^3}, \quad |z| > \frac{1}{2} \tag{3.191}$$

$$X(z) = \frac{1+(2z)^{-1}}{2(1-(2z)^{-1})^3}, \quad |z| > \frac{1}{2} \tag{3.192}$$

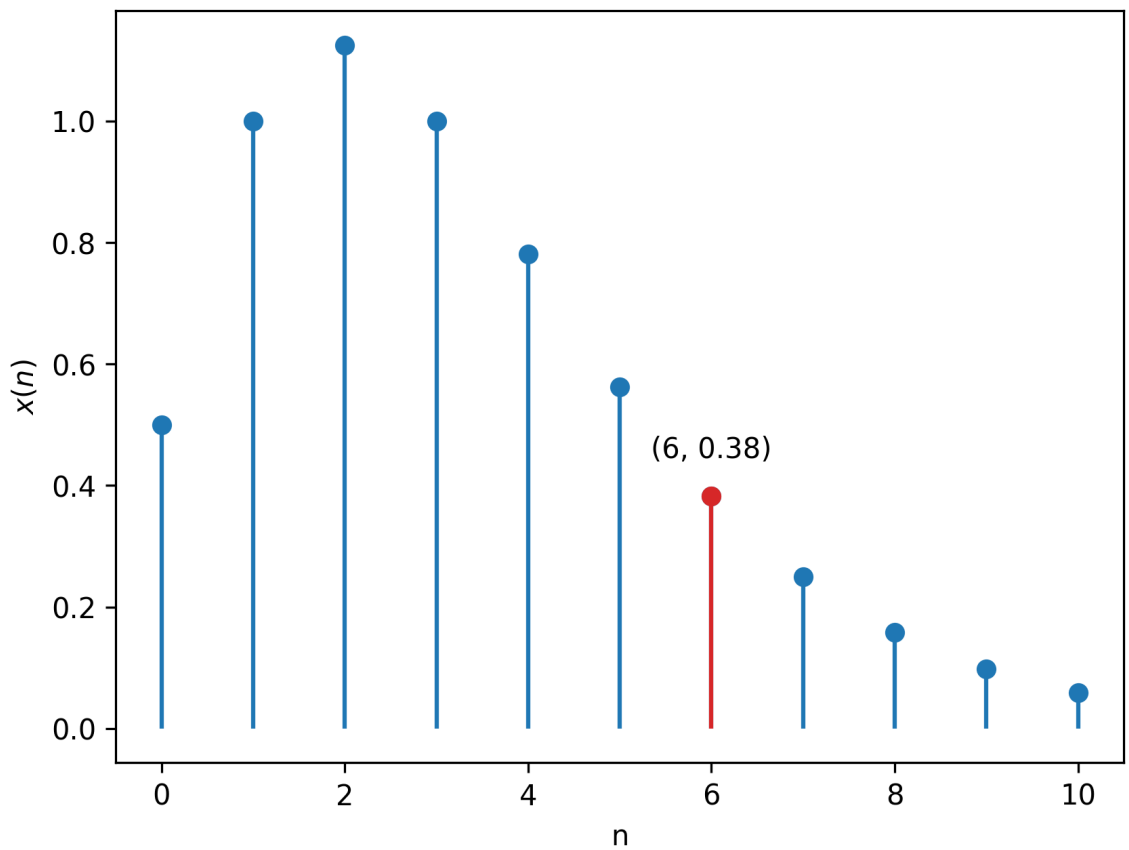

Figure 3.22: Stem plot of $x(n)$

3.0.23 Find sum to n terms of the following series:

$\frac{1}{1\times2} + \frac{1}{2\times3} + \frac{1}{3\times4} + \dots$ (NCERT 11.9.4.4) **Solution:**

3.0.24 1x2x3 + 2x3x4 + 3x4x5 +.....

Solution:

3.0.25 Find the sum of the following series up to n terms:

(a) $5 + 55 + 555 + \ldots$

(b) $.6 + .66 + .666 + \ldots$

Solution:

3.0.26 Find a_9 in the sequence $a_n = (-1)^{n-1} n^3$

Solution:

3.0.27 Find the 20th term in this series.

$$2 \times 4 + 4 \times 6 + 6 \times 8 \cdots + n\, terms$$

Solution:

3.0.28 Q10) The sum of three numbers in G.P. is 56. If we subtract 1, 7, 21 from these numbers in that order, we obtain an arithmetic progression. Find the numbers.

Solution:

3.0.29 Find the sum to n terms for the given series: $3 \times 8 + 6 \times 11 + 9 \times 14 + ...$ **Solution:**

3.0.30 Find the sum to n terms of the series:

$$1^2 + \left(1^2 + 2^2\right) + \left(1^2 + 2^2 + 3^2\right) + ... \qquad \text{(NCERT 11.9.4.7)}$$

Solution:

3.0.31 Find a GP for which sum of the first two terms is -4 and the fifth term is 4 times the third term.

Solution: From Table 3.21:

Parameter	Description	Value
$x(0)$	First term of AP	–
r	Common ratio	–
$x(n)$	General term of given AP	$x(0)r^n u(n)$
$x(0)+x(1)$	sum of 1st and 2nd term	-4
$\frac{x(4)}{x(2)}$	Ratio of 5th and 3rd term	4

Table 3.21: Input Parameters

$$x(0)r^4 = 4x(0)r^2 \tag{3.193}$$

$$\implies r = \pm 2 \tag{3.194}$$

From Table 3.21 and (3.194) :

$$x(0)r + x(0) = -4 \tag{3.195}$$

$$\implies x(0) = \frac{-4}{r+1} \tag{3.196}$$

$$x(0) = \begin{cases} \frac{-4}{3}, & r = +2 \\ 4, & r = -2 \end{cases} \tag{3.197}$$

$$X(z) = \frac{x(0)}{1 - rz^{-1}} \quad , |z| > |r| \tag{3.198}$$

$$X(z) = \begin{cases} \frac{4}{3(2z^{-1}-1)}, & r = +2 \\ \frac{4}{1+2z^{-1}}, & r = -2 \end{cases} \tag{3.199}$$

$$|z| > 2$$

3.0.32 Find the sum of the following series up to n terms and obtain the Z-transform:

$$\ldots + 0 + \frac{1^3}{1} + \frac{1^3 + 2^3}{1+3} + \frac{1^3 + 2^3 + 3^3}{1+3+5} + \ldots$$

Solution:

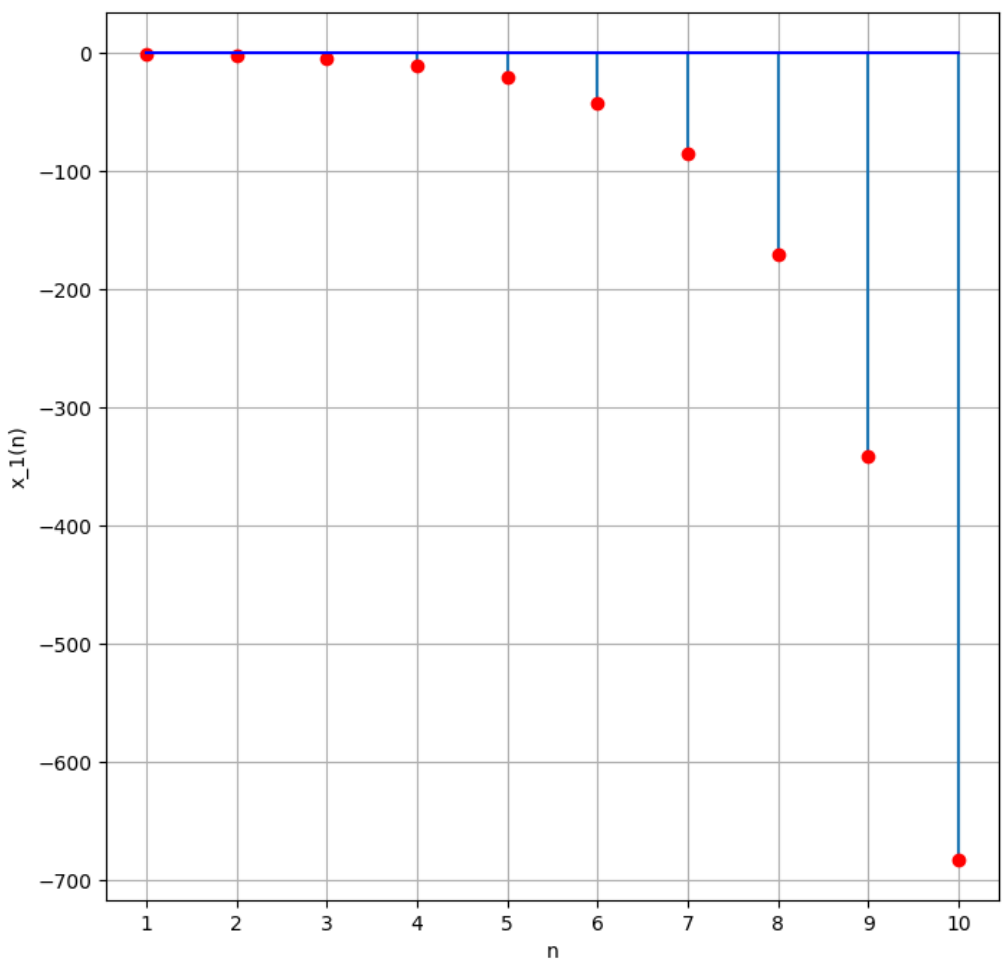

Figure 3.23: Representation of x(n) for $r = 2$

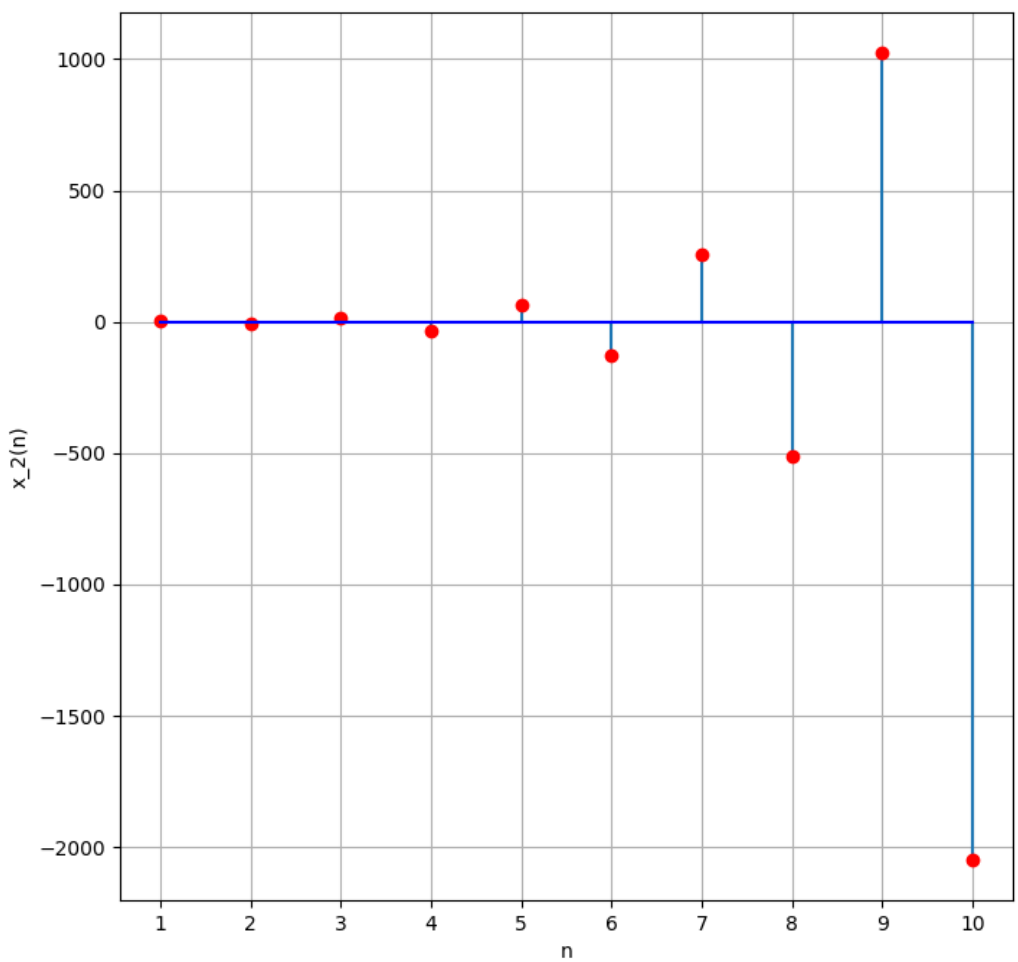

Figure 3.24: Representation of x(n) for $r = -2$

Chapter 4

Sequences

4.0.1 Find the number of terms in each of the following APs.

(a) 7, 13, 19, ... 205

(b) 18, $15\frac{1}{2}$, 13, ... -47

Solution: The number of terms in the AP x(n) is given by:

Parameter	**Used to denote**	**Values**
$x_i(n)$	n^{th} term of ith series $(i = (1, 2))$	$(x_i(0) + nd_i)\, u(n)$
$x_i(0)$	First term of ith AP	$x_1(0) = 7$ $x_2(0) = 18$
d_i	Commmon difference of ith AP	$d_1 = 6$ $d_2 = -2.5$

Table 4.1: Parameter Table

$$\frac{x(n) - x(0)}{d} + 1 \tag{4.1}$$

$$X_i(z) = \frac{x_i\,(0)}{1 - z^{-1}} + d_i \frac{z^{-1}}{\left(1 - z^{-1}\right)^2} \text{ , for i=1,2} \tag{4.2}$$

$$\text{ROC} : |z| > 1 \text{ as it is an AP} \tag{4.3}$$

(a)

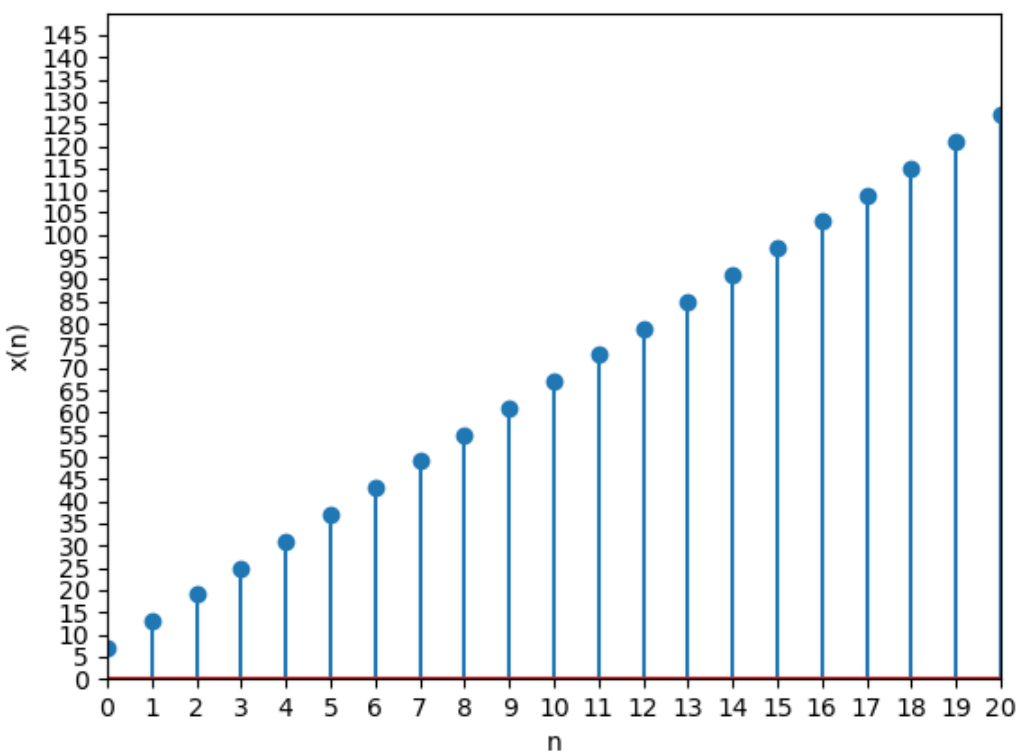

Figure 4.1: Plot of $x_1(n)$

$$x_1\,(n) = (7 + (n)\,6)\,u\,(n) \tag{4.4}$$

Using the values in Table 4.1 and equation (4.1),

$$k_1 = \frac{205 - 7}{6} + 1 = 34 \tag{4.5}$$

Using the values in Table 4.1 and equation (4.2) :

$$X_1\,(z) = \frac{7 - z^{-1}}{\left(1 - z^{-1}\right)^2} \tag{4.6}$$

ROC is $|z| > 1$

(b)

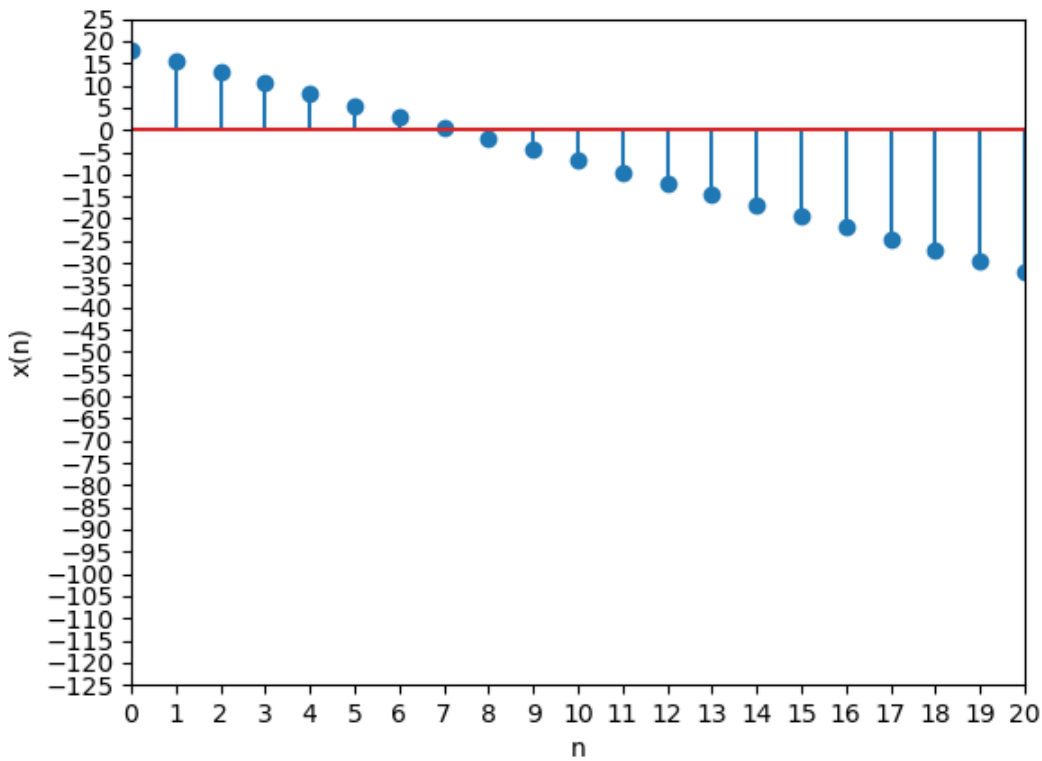

Figure 4.2: Plot of $x_2(n)$

$$x_2\,(n) = (18 + n\,(-2.5)\,u\,(n)) \tag{4.7}$$

Using the values in Table 4.1 and equation (4.1),

$$k_2 = \frac{-47 - 18}{-2.5} + 1 = 27 \tag{4.8}$$

Using the values in Table 4.1 and equation (4.2) :

$$X_2(z) = \frac{18 - (20.5)\, z^{-1}}{(1 - z^{-1})^2} \tag{4.9}$$

ROC is $|z| > 1$.

4.0.2 For what value of n, are the nth terms of two A.Ps: 63, 65, 67,. . . and 3, 10, 17,. . . equal?

Solution:

$$x_i(n) = x(0)\,u(n) + dnu(n) \tag{4.10}$$

$$X(z) = \frac{x(0)}{1 - z^{-1}} + \frac{dz^{-1}}{(1 - z^{-1})^2} \quad |z| > 1 \tag{4.11}$$

(a)

$$x_1(n) = 63u(n) + 2nu(n) \tag{4.12}$$

$$X_1(z) = \frac{63}{1 - z^{-1}} + \frac{2z^{-1}}{(1 - z^{-1})^2} \quad |z| > 1 \tag{4.13}$$

Parameter	Sub-question	Description	Value
$x_i(0)$	$x_1(0)$	1st term of 1st A.P.	63
	$x_2(0)$	1st term of 2nd A.P.	3
d_i	d_1	Common difference of 1st A.P.	2
	d_2	Common difference of 2nd A.P.	7

Table 4.2: input values

(b)

$$x_2(n) = 3u(n) + 7nu(n) \tag{4.14}$$

$$X_2(z) = \frac{3}{1-z^{-1}} + \frac{7z^{-1}}{(1-z^{-1})^2} \quad |z| > 1 \tag{4.15}$$

(c) given,

$$x_1(n) = x_2(n) \tag{4.16}$$

$$\therefore 63 + 2n = 7n + 3 \tag{4.17}$$

$$\implies n = 12 \tag{4.18}$$

4.0.

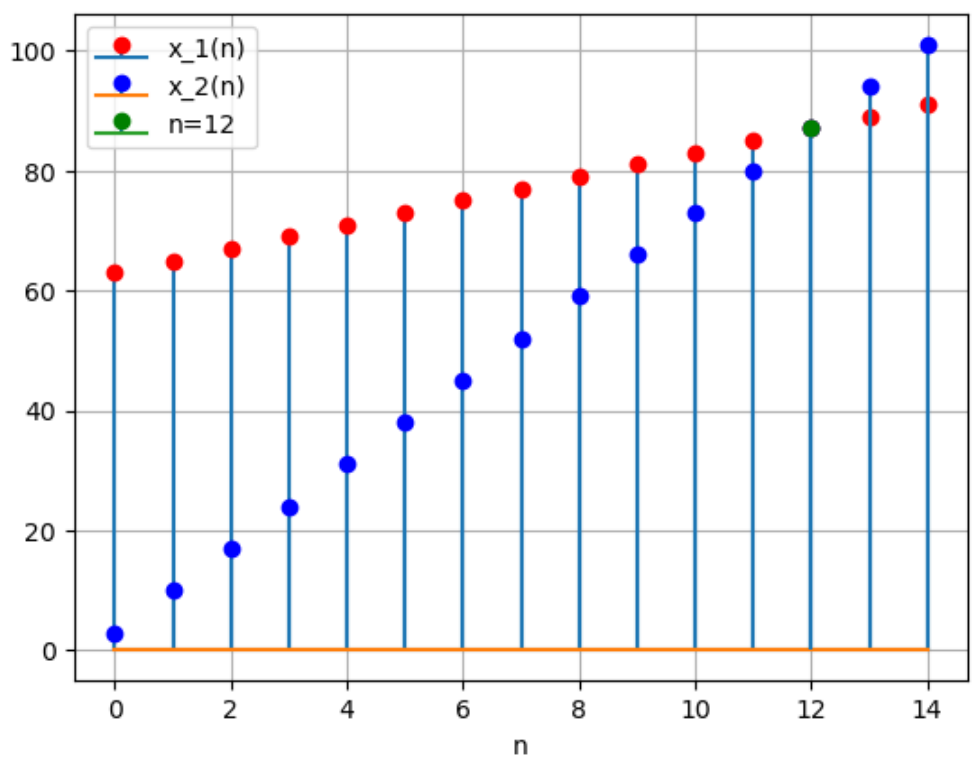

Figure 4.3: Graphs of $x_1(n)$ and $x_2(n)$ and both are equal at $n = 12$

Solution:

3 Two APs have the same common difference.The difference between their 100th terms is 100,what is the difference between their 1000th terms?

$$x(n) = \{x(0) + nd\}u(n) \tag{4.19}$$

$$x(99) - y(99) = 100 \tag{4.20}$$

$$\implies (x(0) + 99d) - (y(0) + 99d) = 100 \tag{4.21}$$

$$\implies x(0) - y(0) = 100 \tag{4.22}$$

$$x(n) - y(n) = (x(0) + nd) - (y(0) + nd) \tag{4.23}$$

$$= x(0) - y(0) \tag{4.24}$$

$$= 100 \tag{4.25}$$

$$\implies x(999) - y(999) = 100 \tag{4.26}$$

Variable	**Description**	**Value**
$x(n)$	n^{th} term of X	none
$y(n)$	n^{th} term of Y	none
d	common difference between the terms of AP	none
$x(99) - y(99)$	difference of 99th terms of X and Y	100

Table 4.3: input parameters

Let

$$x(n) = \{101, 106, 111, ...\} \tag{4.27}$$

$$y(n) = \{1, 6, 11, ...\} \tag{4.28}$$

4.0.4 Check whether -150 is a term of the AP: 11,8,5,2,....

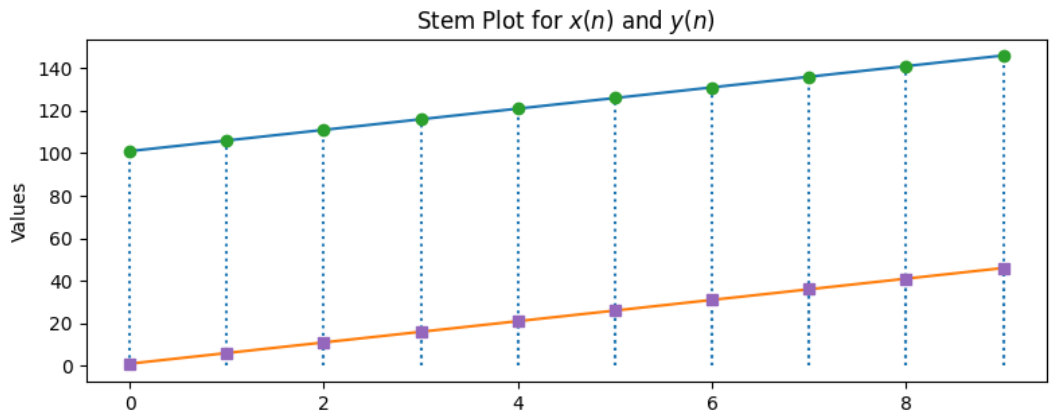

Figure 4.4:

Solution:

$$x(n) = x(0) + nd \tag{4.29}$$

$$n = \frac{x(n) - x(0)}{d} \tag{4.30}$$

$$x(n) - x(0) \equiv 0 \pmod{d} \tag{4.31}$$

On substitutings values

$$-161 \equiv 2 \pmod{-3} \tag{4.32}$$

Thus -150 is not a term of the given AP.

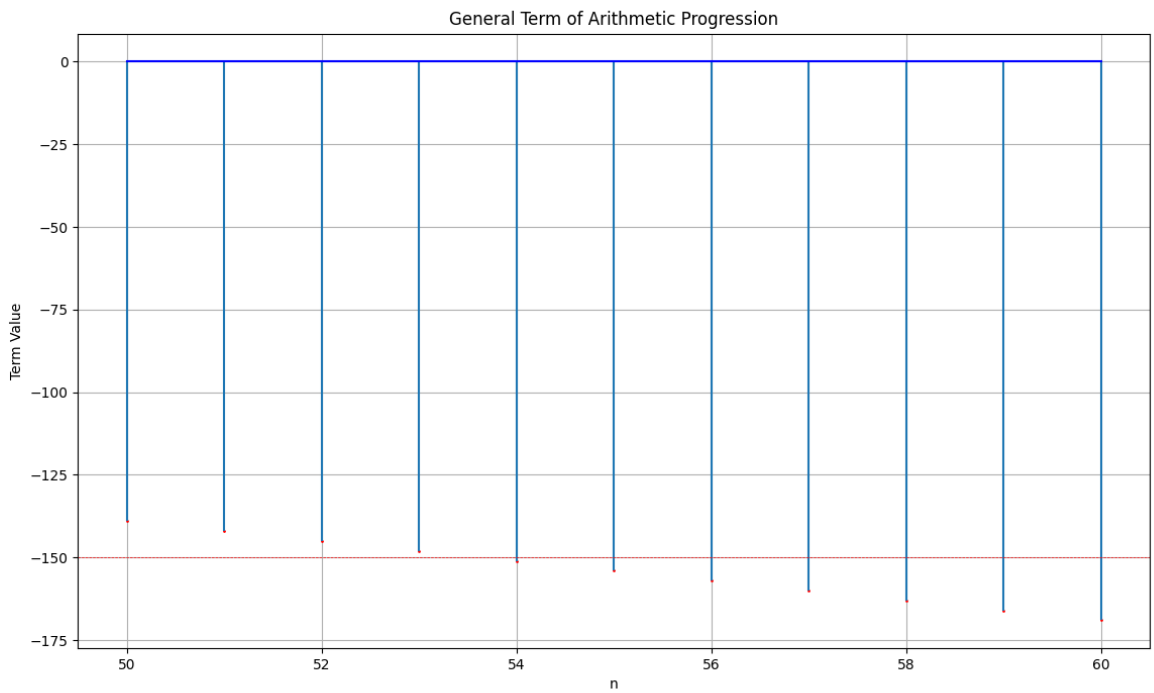

Figure 4.5: Representation of x(n)

$$\boxed{x(n) = (11 - 3n) \times u(n)} \tag{4.33}$$

$$X(z) = \frac{11}{1 - z^{-1}} - \frac{3z^{-1}}{(1 - z^{-1})^2} \quad |z| > 1 \tag{4.34}$$

Variable	Description	Value
$x(0)$	First term of AP	11
d	Common difference	-3
$x(n)$	General term of given AP	None

Table 4.4: Input parameters

4.0.5 Write the first five terms of the sequence $a_n = \frac{n(n^2+5)}{4}$.

Solution:

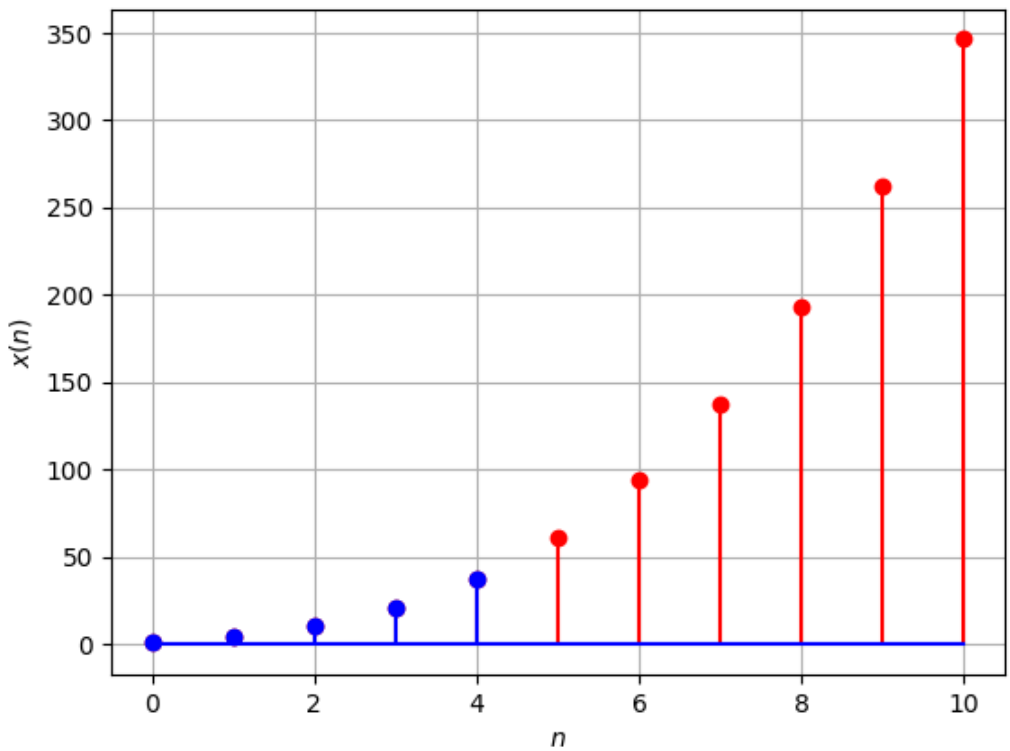

Figure 4.6: Plot of equation(4.35)

$$x(n) = \left(\frac{n^3 + 3n^2 + 8n + 6}{4}\right) u(n) \tag{4.35}$$

$$n^k u(n) \xleftrightarrow{\mathcal{Z}} (-1)^k z^k \frac{d^k}{dz^k} U(z) \tag{4.36}$$

$$nu(n) \overset{\mathcal{Z}}{\longleftrightarrow} \frac{z^{-1}}{(1-z^{-1})^2} \quad |z| > 1 \tag{4.37}$$

$$n^2u(n) \overset{\mathcal{Z}}{\longleftrightarrow} \frac{(z^{-1})(1+z^{-1})}{(1-z^{-1})^3} \quad |z| > 1 \tag{4.38}$$

$$n^3u(n) \overset{\mathcal{Z}}{\longleftrightarrow} \frac{(z^{-1})(1+4z^{-1}+z^{-2})}{(1-z^{-1})^4} \quad |z| > 1 \tag{4.39}$$

Referencing the equations from (4.37), (4.38), and (4.39).

$$x(n) \overset{\mathcal{Z}}{\longleftrightarrow} \frac{(z^{-1})(1+4z^{-1}+z^{-2})}{4(1-z^{-1})^4} + \frac{3(z^{-1})(1+z^{-1})}{4(1-z^{-1})^3} + \frac{2z^{-1}}{(1-z^{-1})^2} + \frac{3}{2(1-z^{-1})} \quad |z| > 1 \tag{4.40}$$

$$x(n) \overset{\mathcal{Z}}{\longleftrightarrow} \frac{3}{2(1-z^{-1})^3} + \frac{3z^{-2}}{2(1-z^{-1})^4} \quad |z| > 1 \tag{4.41}$$

4.0.6 (a) 30th term of the AP: 10, 7, 4, ... is

(b) 11th term of the AP: $-3, -\frac{1}{2}, 2, \ldots$ is

Solution:

Parameter	**value**	**Description**
$x_i(0)$	10	First term
	-3	
d_i	-3	Common difference
	$\frac{5}{2}$	
$x_1(29)$	?	30th term
$x_2(10)$	?	11th term

Table 4.5: Input Parameters

$$x_i(n) = [x_i(0) + nd_i]\, u(n) \tag{4.42}$$

(a)

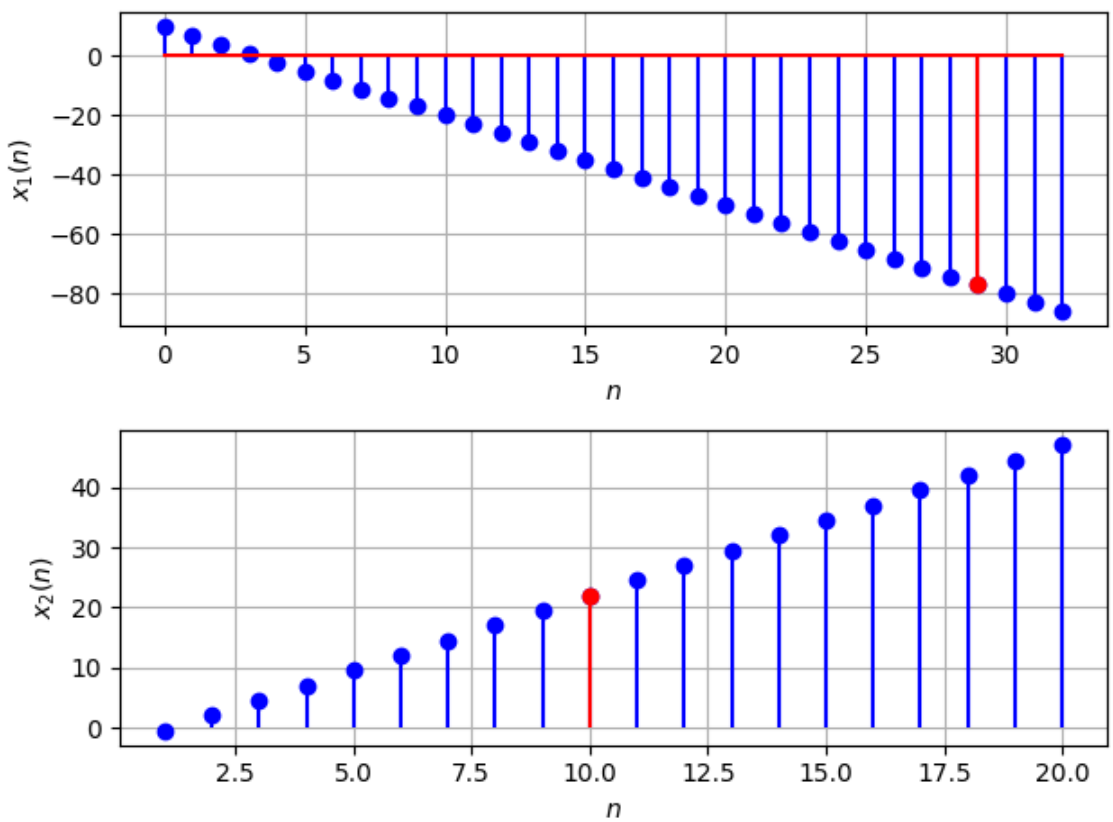

Figure 4.7: stem plots of $x_1(n)$ and $x_2(n)$

From (4.42) Table 4.5 :

$$x_1(n) = [10 - 3n]\, u(n) \tag{4.43}$$

$$x_1(29) = -77 \tag{4.44}$$

$$X_1(z) = \frac{10 - 13z^{-1}}{(1 - z^{-1})^2} \quad |z| > 1 \tag{4.45}$$

(b) From (4.42) and Table 4.5 :

$$x_2(n) = \left[-3 + \frac{5}{2}n\right] u(n) \tag{4.46}$$

$$x_2(10) = 22 \tag{4.47}$$

$$X_2(z) = \frac{5.5z^{-1} - 3}{(1 - z^{-1})^2} \quad |z| > 1 \tag{4.48}$$

4.0.7 Write the first five terms of the sequence whose nth term is $\frac{2n-3}{6}$ and obtain the Z transform of the series **Solution:**

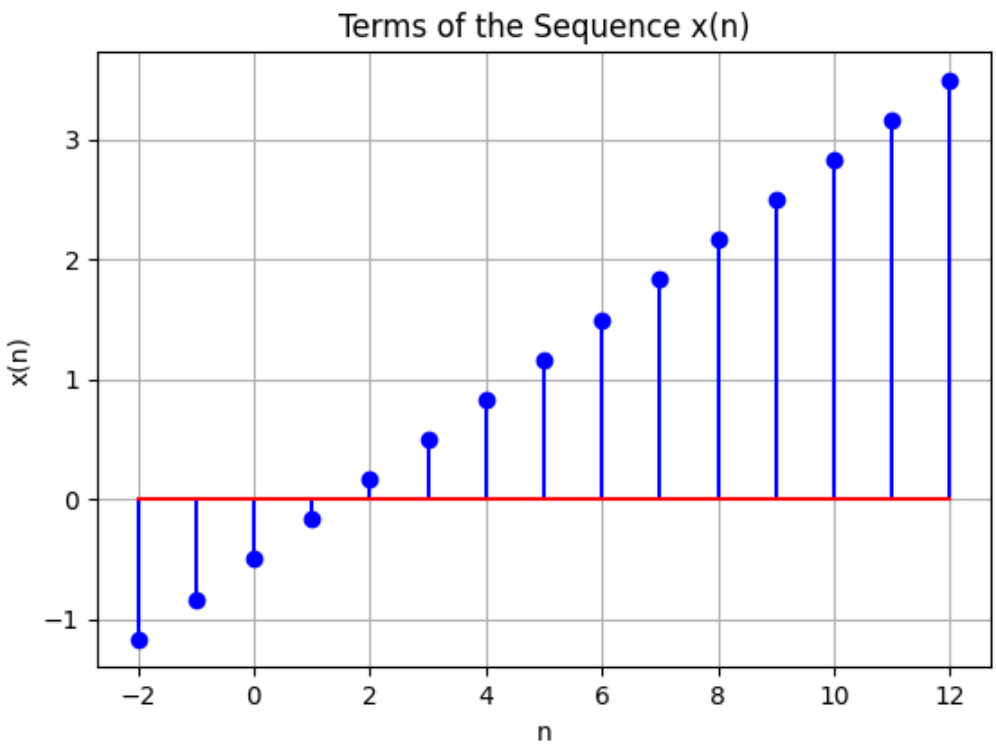

Figure 4.8: Plot of x(n) vs n

$$x\left(n\right)=\frac{2n-1}{6}\left(u\left(n\right)\right) \tag{4.49}$$

$$X(z)=\frac{3z^{-1}-1}{6(1-z^{-1})^2}\quad |z|>1 \tag{4.50}$$

4.0.8 For what values of x, the numbers $-\frac{2}{7}\,,x,-\frac{7}{2}$ are in G.P ?

Solution: Let r be the common ratio

Variable	Description	Value
$x(0)$	First term of the GP	$-\left(\frac{2}{7}\right)$
$x(1)$	Second term of the GP	x
$x(2)$	Third term of the GP	$-\left(\frac{7}{2}\right)$
r	Common ratio of the GP	
$x(n)$	General term	$x(0)\, r^n\, u(n)$

Table 4.6: Variables Used

From Table 4.6:

$$\implies \frac{x}{\left(-\frac{2}{7}\right)} = \frac{\left(-\frac{7}{2}\right)}{x} = r \tag{4.51}$$

$$x^2 = \left(-\frac{2}{7}\right) \cdot \left(-\frac{7}{2}\right) \tag{4.52}$$

$$x = \pm 1 \tag{4.53}$$

$$\implies r = \pm\frac{7}{2} \tag{4.54}$$

The signal corresponding to this is

$$x(n) = \left(-\frac{2}{7}\right)\left(\pm\frac{7}{2}\right)^n u(n) \tag{4.55}$$

Applying z-Transform :

$$\implies X_1(z) = \left(\frac{1}{7}\right)\left(\frac{4}{7z^{-1}+2}\right) \quad |z| > \frac{7}{2} \tag{4.56}$$

$$\implies X_2(z) = \left(\frac{1}{7}\right)\left(\frac{4}{7z^{-1}-2}\right) \quad |z| > \frac{7}{2} \tag{4.57}$$

4.0.

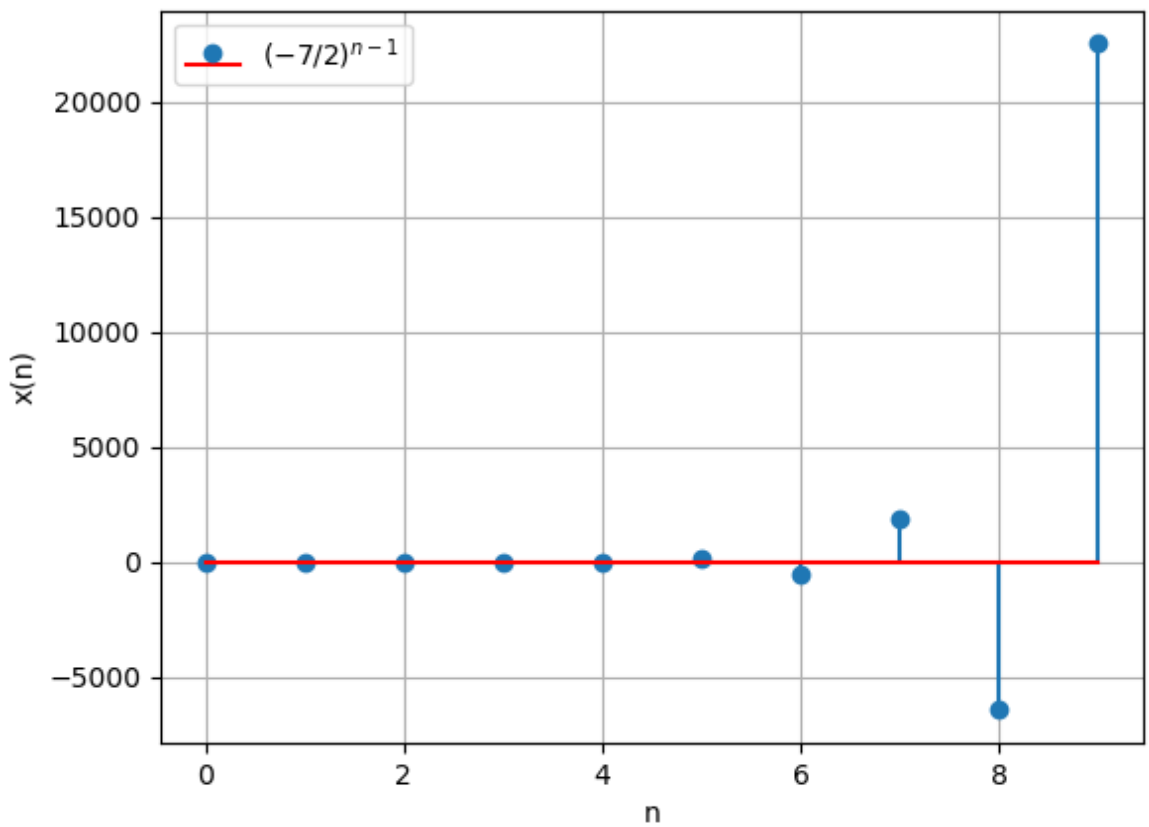

Figure 4.9: Stem Plot of x_1(n)

Solution:

9 Find the 20th and n^{th} terms of the G.P $\frac{5}{2}$, $\frac{5}{4}$, $\frac{5}{8}$,.....

From Table 4.7: Z-Transform of $x(n)$:

$$\implies X(z) = \frac{5}{2}\left(\frac{1}{1-\frac{z^{-1}}{2}}\right); \left\{z \in \mathbb{C} : |z| > \frac{1}{2}\right\} \tag{4.58}$$

4.0.

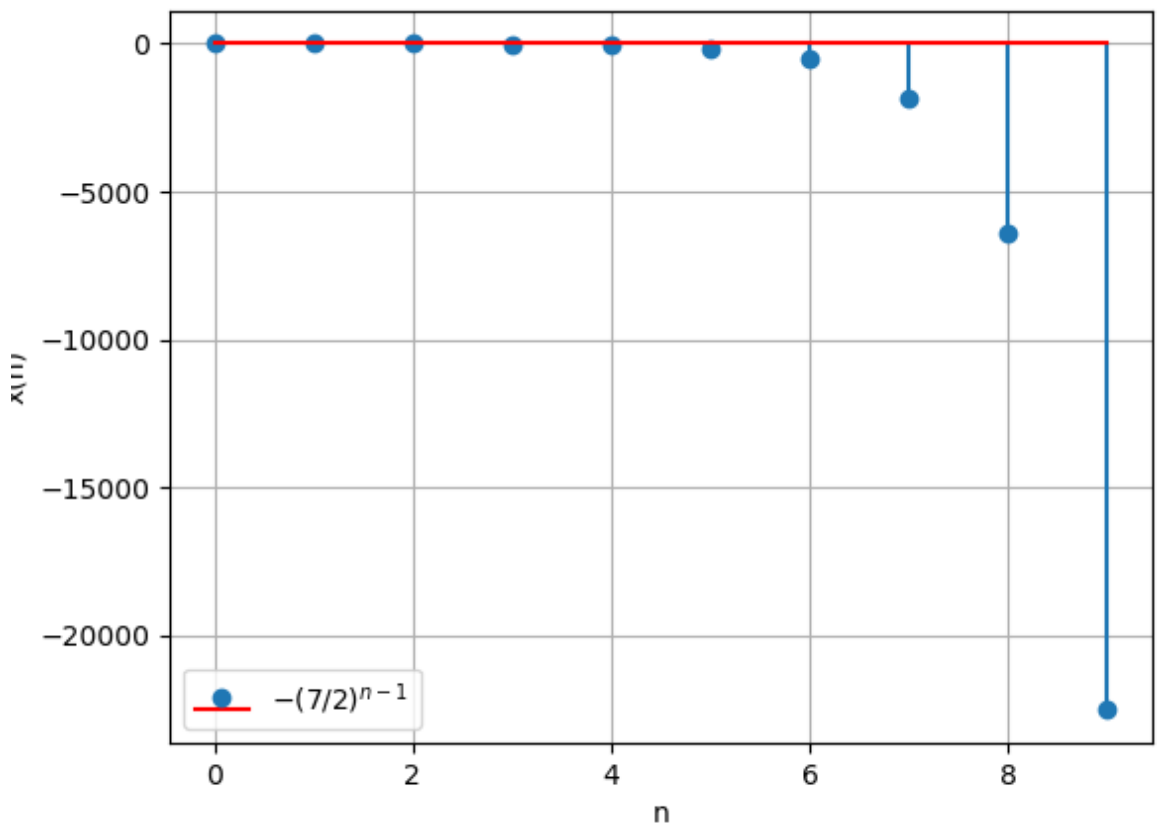

Figure 4.10: Stem Plot of $x_2(n)$

10 Which term of the following sequences:

(a) 2,2$\sqrt{2}$,4. . . is 128 (b) $\sqrt{3}$,3,3$\sqrt{3}$. . . is 729

(c) $\frac{1}{3}, \frac{1}{9}, \frac{1}{27} \ldots$ is $\frac{1}{19683}$

Solution: For a general GP series and $k > 0$,

$$x(k) = x(0)\, r^k \tag{4.59}$$

$$\therefore k = \log_r \frac{x(k)}{x(0)} \tag{4.60}$$

Parameter	**Description**	**Value**
$x(0)$	First Term	$\frac{5}{2}$
$r = \frac{x(1)}{x(0)}$	Common Ratio	$\frac{1}{2}$
$x(n)$	n^{th} Term	$\frac{5}{2}\left(\frac{1}{2}\right)^{n} \cdot u(n)$
$x(19)$	20th Term	$\frac{5}{2}\left(\frac{1}{2}\right)^{19}$
$u(n)$	Unit step function	

Table 4.7: Parameters

And the Z-transform $X(z)$:

$$X(z) = \frac{x(0)}{1 - rz^{-1}} \quad |z| > |r| \tag{4.61}$$

(a)

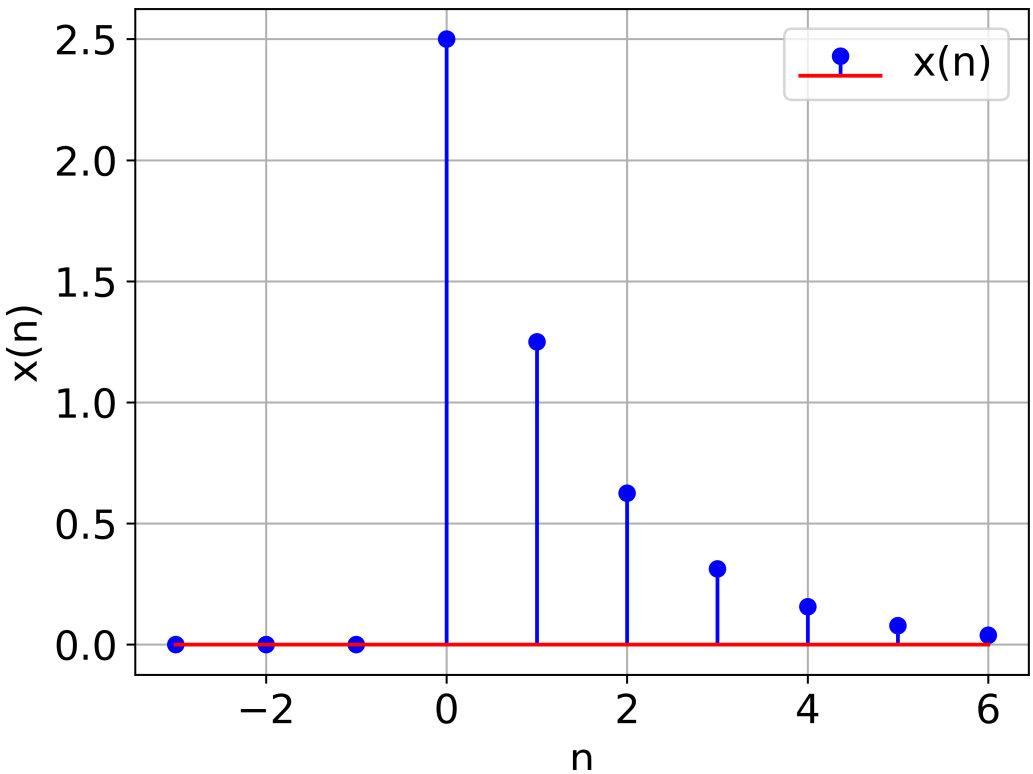

Figure 4.11:

By Table 4.8, (4.60) and Table 4.8:

$$x_1(n) = x_1(0)\, r_1^n u(n) \tag{4.62}$$

$$k_1 = \log_{r_1} \frac{128}{x_1(0)} \tag{4.63}$$

$$\therefore k_1 = 12 \tag{4.64}$$

$$X_1(z) = \frac{2}{1 - \sqrt{2}z^{-1}} \quad |z| > \sqrt{2} \tag{4.65}$$

(b)

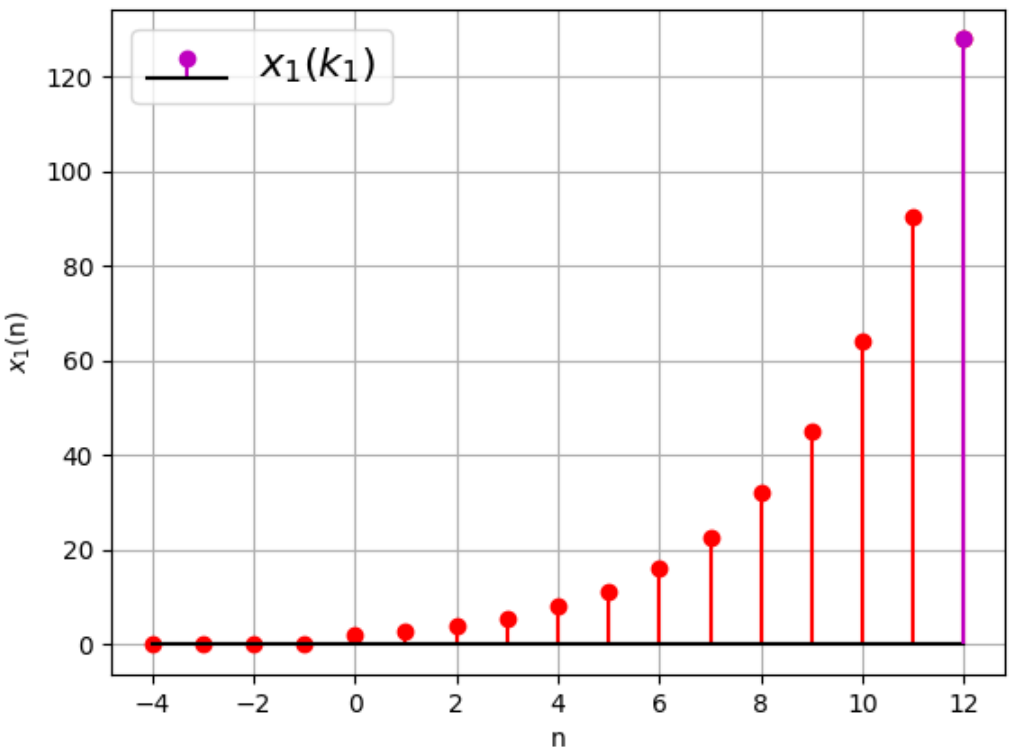

Figure 1: Plot of $x_1(n)$ vs n. See Table 4.8

By (4.60), (4.61) and Table 4.8:

$$x_2(n) = x_2(0)\, r_2^n u(n) \tag{4.66}$$

$$k_2 = \log_{r_2} \frac{729}{x_2(0)} \tag{4.67}$$

$$\therefore k_2 = 11 \tag{4.68}$$

$$X_2(z) = \frac{\sqrt{3}}{1 - \sqrt{3} z^{-1}} \quad |z| > \sqrt{3} \tag{4.69}$$

(c) By (4.60), (4.61) and Table 4.8:

$$x_3(n) = x_3(0)\, r_3^n u(n) \tag{4.70}$$

$$k_3 = \log_{r_3} \frac{1}{19683 x_3(0)} \tag{4.71}$$

$$\therefore k_3 = 8 \tag{4.72}$$

$$X_3(z) = \frac{1}{3 - z^{-1}} \quad |z| > \frac{1}{3} \tag{4.73}$$

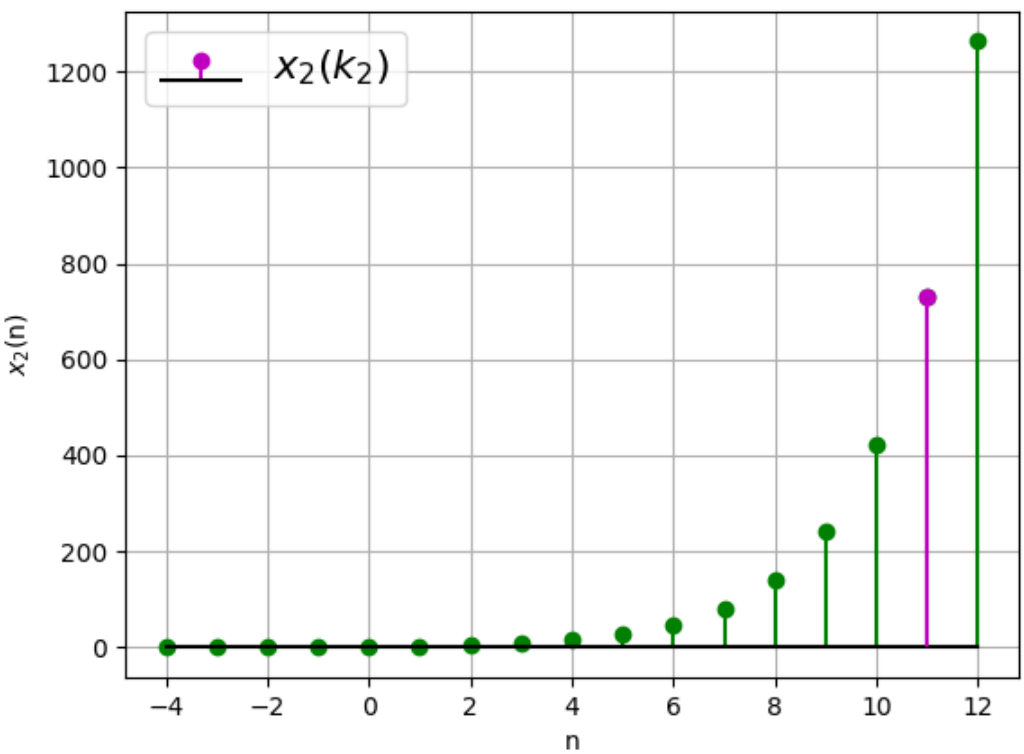

Figure 2: Plot of $x_2(n)$ vs n. See Table 4.8

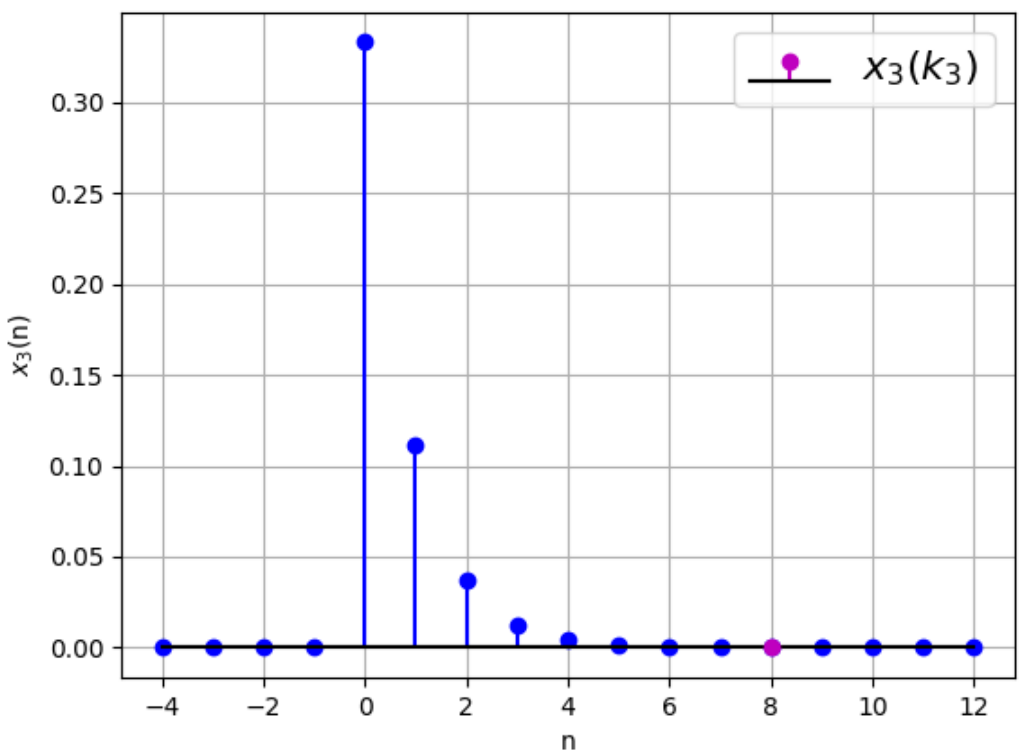

Figure 3: Plot of $x_3(n)$ vs n. See Table 4.8

Find the 20th and n^{th} terms of the G.P $\frac{5}{2}$, $\frac{5}{4}$, $\frac{5}{8}$,.....

Parameter	**Description**	**Value**
r_i	Common ratio of G.P (a),(b),(c)	$\sqrt{2}, \sqrt{3}, \frac{1}{3}$
$x_i(0)$	Initial Values	$2, \sqrt{3}, \frac{1}{3}$
$x_i(k_i)$	Given Values	$128, 729, \frac{1}{19683}$
k_i	Desired index	$12, 11, 8$
$x_i\,(n)$	Series	$x_i\,(0)\,r_i^n u\,(n)$
$X_i\,(z)$	Z-Transform of $x_i\,(n)$	$\frac{x(0)}{1-rz^{-1}}$

Table 4.8: Table of parameters

4.0.11 The number of bacteria in a certain culture doubles every hour. If there were 30 bacteria present in the culture originally, how many bacteria will be present at the end of 2nd hour, 4th hour and n^{th} hour?

Solution: From Table 4.9:

Parameter	Value	Description
$x(0)$	30	Initial no. of bacteria
r	2	Ratio of no. of bacteria at end of hour to start of hour (Common Ratio)
$x(n)$	$r^n x(0)u(n)$	n^{th} term of the GP

Table 4.9: Input Parameters

$$x(2) = 120 \tag{4.74}$$

$$x(4) = 480 \tag{4.75}$$

$$x(n) = 30(2^n)u(n) \tag{4.76}$$

$$X(z) = \frac{30z^{-1}}{1 - 2z^{-1}} \quad |z| > 2 \tag{4.77}$$

4.0.12 Ramkali saved Rs 5 in the first week of a year and then increased her weekly savings by Rs 1.75. If in the nth week, her weekly savings become Rs 20.75, find n.

Solution:

Parameter	Value	Description
$x(0)$	5	First term of AP
d	1.75	Common difference of AP
$x(n)$	20.75	n^{th} term of AP

Table 4.10: Parameter List

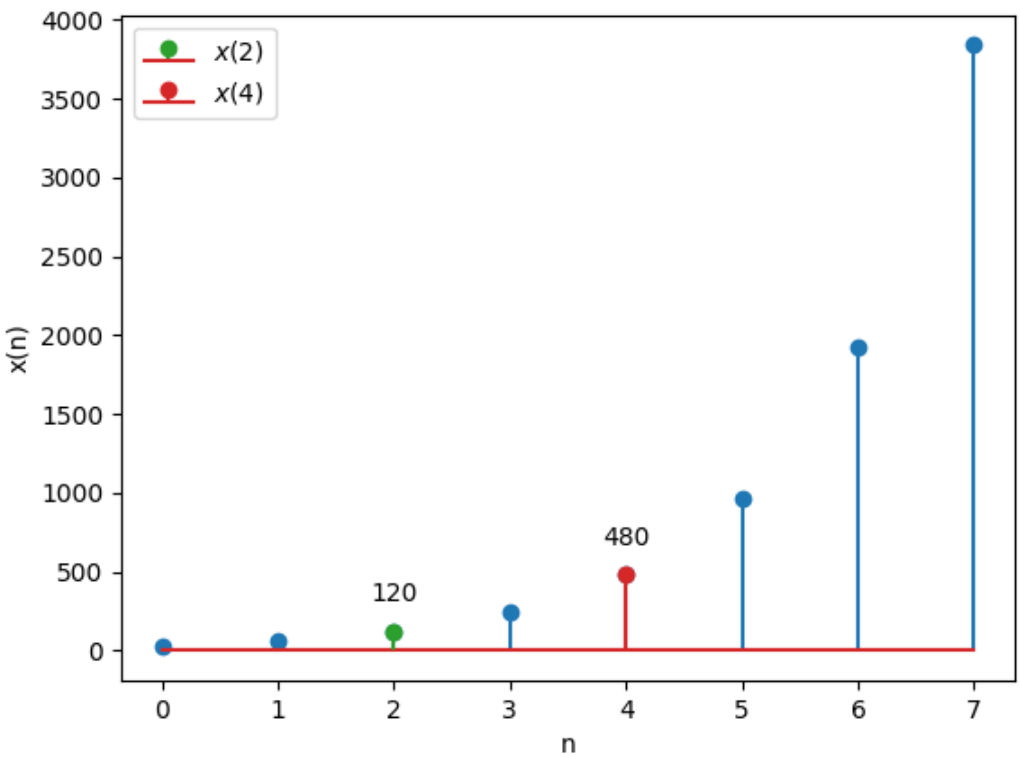

Figure 4.15: Plot of $x(n)$ vs n. See Table 4.9 for details.

$$x(n) = x(0) + (n)(d) \tag{4.78}$$

$$20.75 = 5 + (n)(1.75) \tag{4.79}$$

$$\implies 15.75 = (n)(1.75) \tag{4.80}$$

$$\implies n = \frac{15.75}{1.75} \tag{4.81}$$

$$\implies n = 9 \tag{4.82}$$

$$x(n) = 5u(n) + 1.75nu(n) \tag{4.83}$$

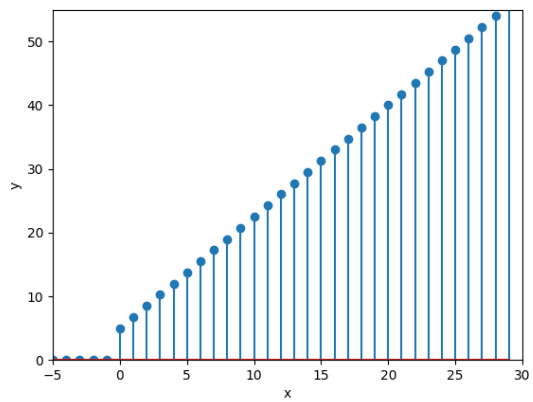

Figure 4.16: Plot of $x(n) = 5 + 1.75n$

The Z-transform of a sequence $x(n)$ is given by:

$$X(z) = \frac{5z^{-1}}{1 - z^{-1}} + \frac{1.75z^{-1}}{(1 - z^{-1})^2}; |z| > 1 \tag{4.84}$$

4.0.13 Show that the sum of $(m + n)^{th}$ and $(m - n)^{th}$ terms of an $A.P.$, is equal to twice the mth terms.

Solution:

For an AP,

$$x(n) = [x(0) + nd]u(n) \tag{4.85}$$

$$\implies x(m + n) + x(m - n) = [x(0) + (m + n)d] + [x(0) + (m - n)d] \tag{4.86}$$

$$= 2[x(0) + md] \tag{4.87}$$

$$\therefore x(m + n) + x(m - n) = 2x(m) \tag{4.88}$$

PARAMETER	VALUE	DESCRIPTION
$x(0)$	$x(0)$	First term
d	d	common difference
$x(n)$	$[x(0)+nd]u(n)$	General term of the series

Table 4.11: Parameter Table1

4.0.14 The sum of the first three terms of a G.P is 39/10 and their product is 1. Find the common ratio and the terms.

Solution:

$$y(n) = x(0)\left(\frac{r^{n+1}-1}{r-1}\right)u(n) \tag{4.89}$$

From Table 4.13 and (4.89) :

$$y(2) = x(0)\left(\frac{r^3-1}{r-1}\right) \tag{4.90}$$

$$\frac{39}{10} = x(0)\left(r^2+r+1\right) \tag{4.91}$$

$$\implies \frac{39r}{10} = r^2+r+1 \quad (\because x(0)r = 1) \tag{4.92}$$

$$\implies (2r-5)(5r-2) = 0 \tag{4.93}$$

$$\implies r = \frac{2}{5} \quad or \quad \frac{5}{2} \tag{4.94}$$

(a)

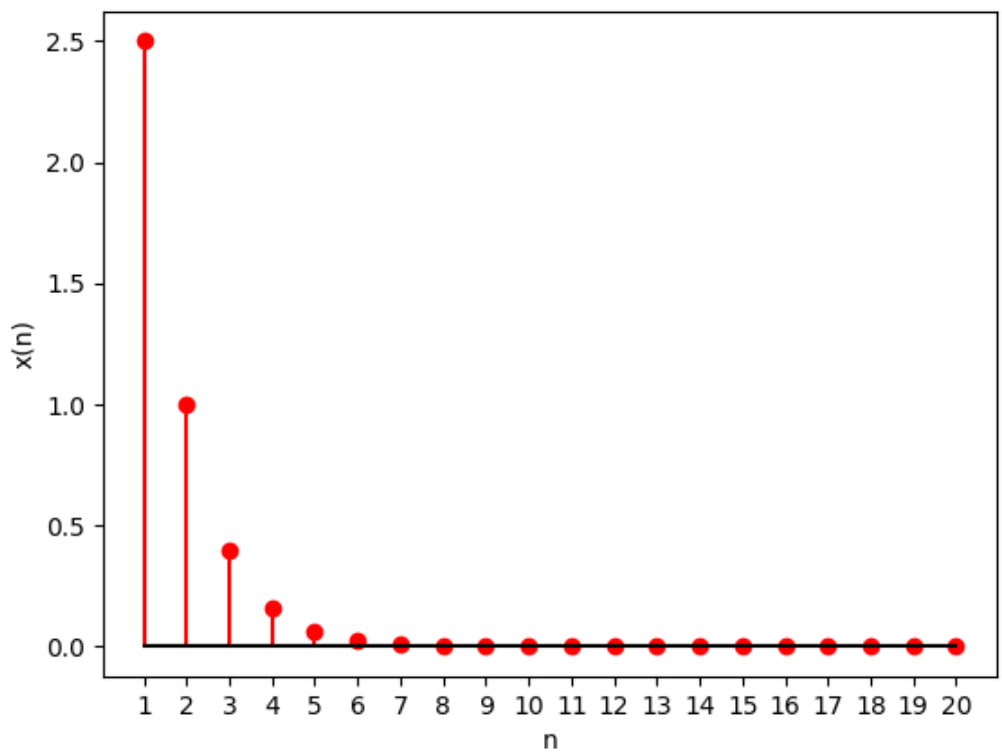

Figure 4.17: stem plots of GP if $r = \frac{2}{5}$

If $r = \frac{2}{5}$, then terms are $\frac{5}{2}$, 1, $\frac{2}{5}$.

(b)

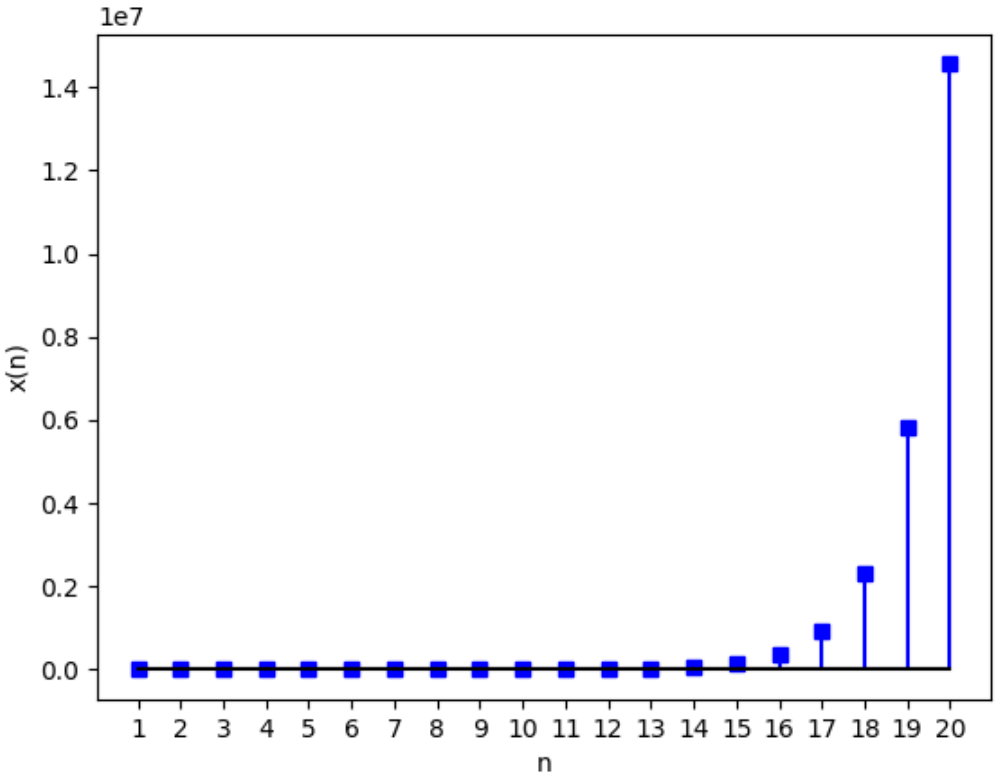

Figure 4.18: stem plots of GP if $r = \frac{5}{2}$

If $r = \frac{5}{2}$, then terms are $\frac{2}{5}$, 1, $\frac{5}{2}$.

4.0.15 The ratio of the A.M and G.M of two positive numbers a and b is $m : n$. Show that $a : b = \left(m + \sqrt{m^2 - n^2}\right) : \left(m - \sqrt{m^2 - n^2}\right)$.

Solution: Expressing A.M and G.M in terms of a and b:

$$\frac{a+b}{2\sqrt{ab}} = \frac{m}{n} \tag{4.95}$$

Let's assume that $x = \sqrt{\frac{a}{b}}$. Then, we have:

$$\frac{a}{b} = x^2 \tag{4.96}$$

Substituting the value of x in equation (4.95):

$$\frac{1+x^2}{2x} = \frac{m}{n} \tag{4.97}$$

$$\frac{1}{x} + x = \frac{2m}{n} \tag{4.98}$$

$$x^2 - \frac{2m}{n}x + 1 = 0 \tag{4.99}$$

$$\implies x = \frac{m}{n} \pm \frac{\sqrt{m^2-n^2}}{n} \tag{4.100}$$

Since $x = \sqrt{\frac{a}{b}}$, x must be positive.

$$x = \frac{m+\sqrt{m^2-n^2}}{n} \tag{4.101}$$

Referencing the value of x from equation(4.96).

$$\frac{a}{b} = \left(\frac{m+\sqrt{m^2-n^2}}{n}\right)^2 \tag{4.102}$$

Multiplying both the numerator and denominator with $\left(m-\sqrt{m^2-n^2}\right)$:

$$\frac{a}{b} = \frac{1}{n^2}\frac{\left(m+\sqrt{m^2-n^2}\right)^2\left(m-\sqrt{m^2-n^2}\right)}{\left(m-\sqrt{m^2-n^2}\right)} \tag{4.103}$$

$$\implies a : b = \left(m+\sqrt{m^2-n^2}\right) : \left(m-\sqrt{m^2-n^2}\right) \tag{4.104}$$

nth term of the AP :

$$y(n) = [a + n(b-a)]\, u(n) \tag{4.105}$$

$$n^k u(n) \overset{\mathcal{Z}}{\longleftrightarrow} (-1)^k z^k \frac{d^k}{dz^k} U(z) \tag{4.106}$$

$$u(n) \overset{\mathcal{Z}}{\longleftrightarrow} \frac{1}{(1-z^{-1})} \quad |z| > |1| \tag{4.107}$$

$$nu(n) \overset{\mathcal{Z}}{\longleftrightarrow} \frac{z^{-1}}{(1-z^{-1})^2} \quad |z| > |1| \tag{4.108}$$

Referencing the equations from (4.107),(4.108).

$$y(n) \overset{\mathcal{Z}}{\longleftrightarrow} \frac{a}{(1-z^{-1})} + \frac{(b-a)\, z^{-1}}{(1-z^{-1})^2} \quad |z| > |1| \tag{4.109}$$

nth term of the GP :

$$y(n) = a\left(\frac{b}{a}\right)^n u(n) \tag{4.110}$$

$$r^n u(n) \overset{\mathcal{Z}}{\longleftrightarrow} \frac{1}{(1-rz^{-1})} \quad |z| > |r| \tag{4.111}$$

Referencing the equation from (4.111).

$$y(n) \overset{\mathcal{Z}}{\longleftrightarrow} \frac{a^2 z^{-1}}{(a-bz^{-1})} \quad |z| > \left|\frac{b}{a}\right| \tag{4.112}$$

4.0.16 The sum of three numbers in an arithmetic progression (AP) is 24 and the product of those three numbers is 440, find the values of the three numbers.

Solution: The following information is provided in the question:

Let the three numbers in the arithmetic progression be denoted as $x(0)$, $x(1)$, and $x(2)$.

From Table **??**

$$x(0) + x(1) + x(2) = 24 \tag{4.113}$$

$$(x(1) - d) + x(1) + (x(1) + d) = 24 \tag{4.114}$$

$$3x(1) = 24 \tag{4.115}$$

$$\implies x(1) = 8 \tag{4.116}$$

$$x(0) \cdot x(1) \cdot x(2) = 440 \tag{4.117}$$

$$(8 - d) \cdot (8) \cdot (8 + d) = 440 \tag{4.118}$$

$$(8 - d) \cdot (8 + d) = 55 \tag{4.119}$$

$$64 - d^2 = 55 \tag{4.120}$$

$$\implies d = 3 \tag{4.121}$$

$$\implies x(0) = 5 \tag{4.122}$$

$$x(n) = (5 + 3n)\, u(n) \tag{4.123}$$

From equation (B.3.2):

$$X(z) = \frac{5 - 8z^{-1}}{(1 - z^{-1})^2}; \quad |z| > |1| \tag{4.124}$$

Therefore, the required three numbers in AP are 5, 8, and 11.

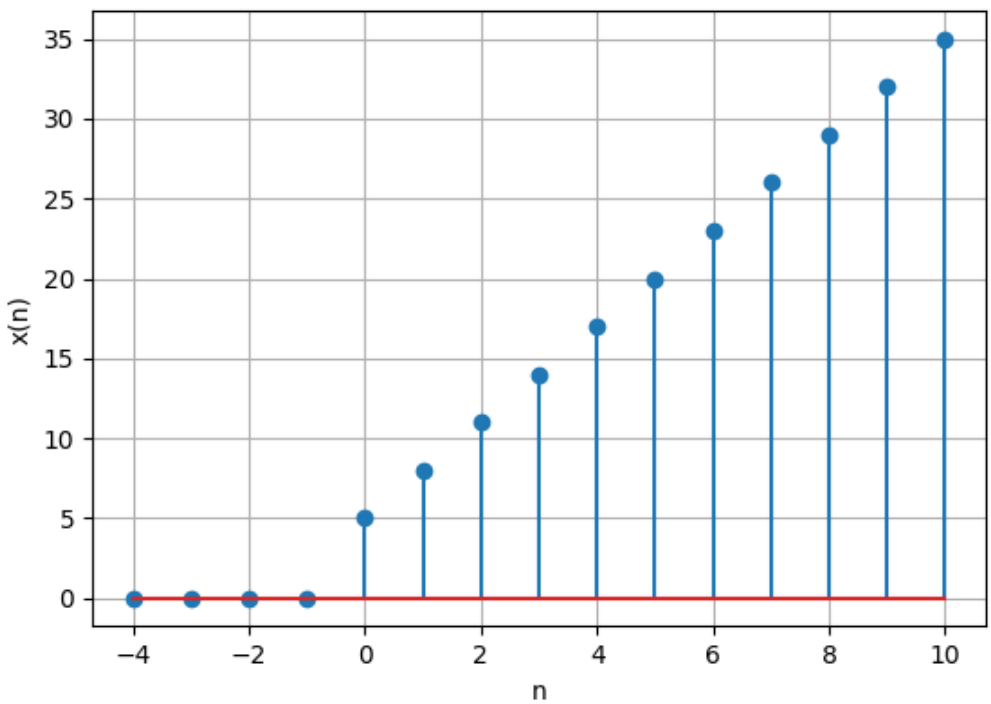

Figure 4.19: stem plots of x(n)

4.0.17 The sum of some terms of G.P. is 315 whose first term and the common ratio are 5 and 2 , respectively. Find the last term and the number of terms.

Solution:

$$x(n) = x(0)r^n u(n) \tag{4.125}$$

From (B.5.4)

$$X(z) = \frac{5}{1 - 2z^{-1}} \quad |z| > |2| \tag{4.126}$$

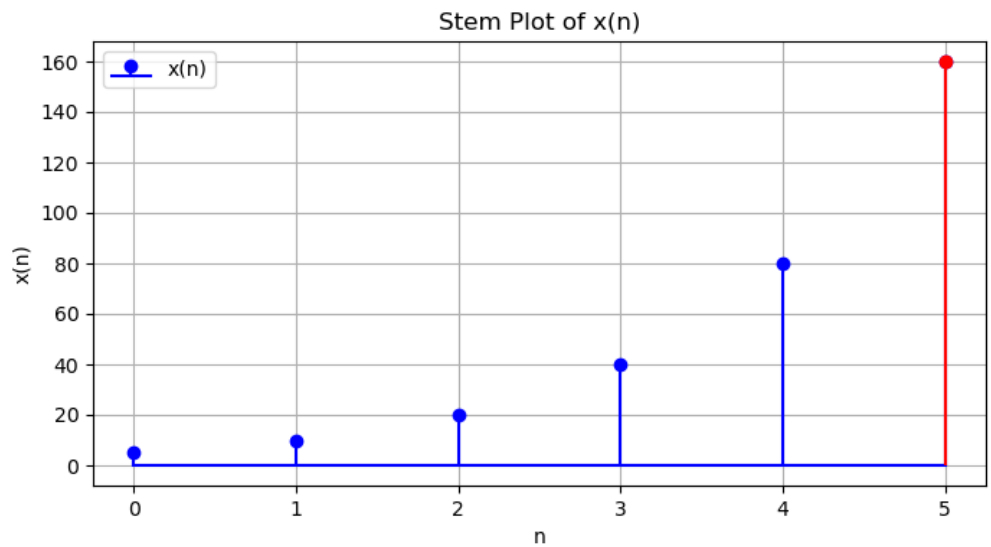

Figure 4.20: Stem plot of x(n)

By contour integration:

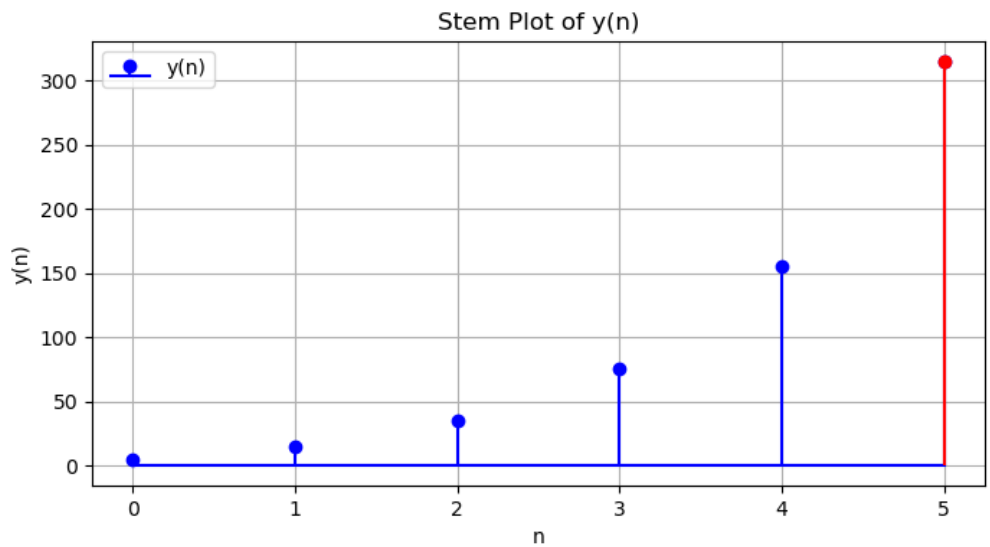

Figure 4.21: Stem plot of y(n)

Solution:

$$y(n) = x(0)\left(\frac{r^{n+1}-1}{r-1}\right)u(n) \tag{4.127}$$

$$315 = 5\left(2^{n+1}-1\right) \tag{4.128}$$

$$\implies n = 5 \tag{4.129}$$

The number of terms is $n+1=6$

From (4.113):

$$x(5) = 5\left(2^5\right) \tag{4.130}$$

$$= 160 \tag{4.131}$$

4.0.18 Find the sum of n terms of the A.P. whose kth term is $5k+1$.

4.0.19 How many 3 digit numbers are divisible by 7?

Solution:

4.0.20 A person writes a letter to four of his friends. He asks each one of them to copy the letter and mail to four different persons with instruction that they move the chain similarly. Assuming that the chain is not broken and that it costs 50 paise to mail one letter. Find the amount spent on the postage when 8th set of letter is mailed.

Solution:

4.0.21 If a, b, c are in A.P.; b, c, d are in G.P and $\frac{1}{c}$, $\frac{1}{d}$, $\frac{1}{e}$ are in A.P. prove that a, c, e are in G.P.

Solution:

4.0.22 Find the 31st term of an AP whose 11th term is 38 and the 16th term is 73.

NCERT 10.5.2.7

Solution:

4.0.23 If $a\left(\frac{1}{b}+\frac{1}{c}\right)$, $b\left(\frac{1}{c}+\frac{1}{a}\right)$, $c\left(\frac{1}{a}+\frac{1}{b}\right)$ are in arithmetic progression (AP), prove that a, b, c are also in AP.

Solution: Common difference can be written as:

$$b\left(\frac{1}{c}+\frac{1}{a}\right)-a\left(\frac{1}{b}+\frac{1}{c}\right)=c\left(\frac{1}{a}+\frac{1}{b}\right)-b\left(\frac{1}{c}+\frac{1}{a}\right) \tag{4.132}$$

$$\implies (b-a)\left(\frac{1}{a}+\frac{1}{b}+\frac{1}{c}\right)=(c-b)\left(\frac{1}{a}+\frac{1}{b}+\frac{1}{c}\right) \tag{4.133}$$

$$\implies b-a=c-b \tag{4.134}$$

Hence proved that a, b, c are in AP.

From table Table 4.15

$$X(z)=x(0)\left(\frac{1}{1-z^{-1}}\right)+d\left(\frac{z^{-1}}{(1-z^{-1})^2}\right) \tag{4.135}$$

$$=a\left(\frac{1}{b}+\frac{1}{c}\right)\left(\frac{1}{1-z^{-1}}\right)+(b-a)\left(\frac{1}{a}+\frac{1}{b}+\frac{1}{c}\right)\left(\frac{z^{-1}}{(1-z^{-1})^2}\right) \quad |z|>1 \tag{4.136}$$

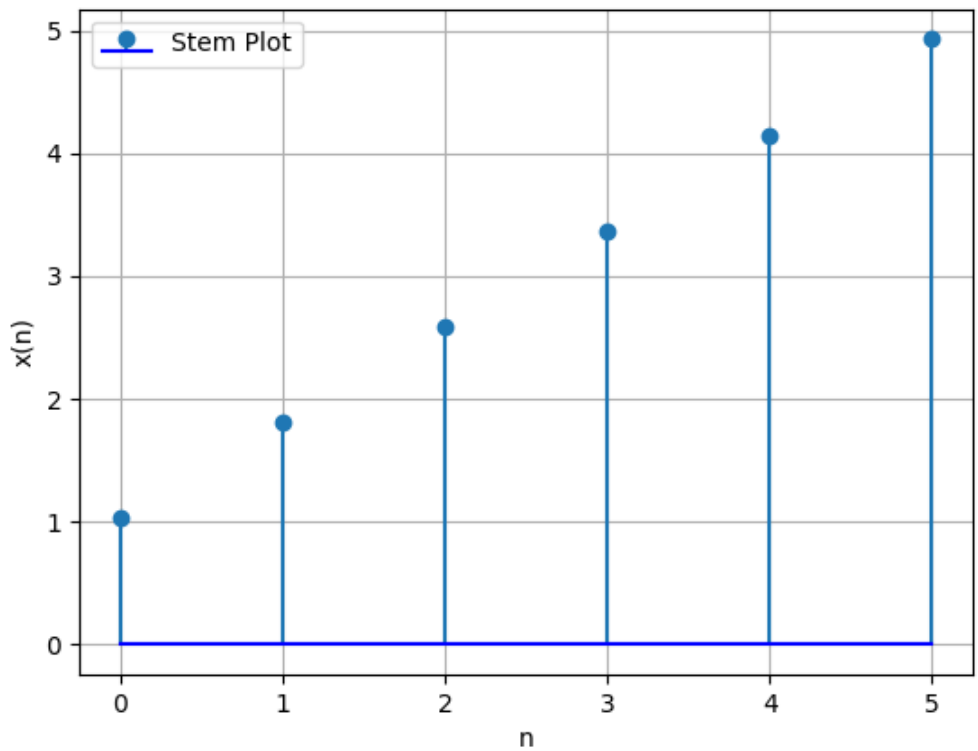

Figure 4.22: graph with value of $a = 3, b = 5, c = 7$

4.0.24 If $\frac{a^n+b^n}{a^{n-1}+b^{n-1}}$ is A.M between a and b, then find value of n.

Solution:

4.0.25 Write the first five terms of the sequence whose n^{th} term is : $x(n) = (-1)^{n-1}5^{n+1}$.

Solution:

$x\left(0\right)$	3
d	2
m	6
n	2
$x\left(m+n\right)$	19
$x\left(m-n\right)$	11
$x\left(m\right)$	15

Table 4.12: Verified Values

Parameter	**Value**	**Description**
$x(0)$		First term
r		Common ratio
$x(0)^3r^3$	1	Product of terms
$x(0)\ +\ x(0)r\ +\ x(0)r^2$	$\frac{39}{10}$	Sum of terms

Table 4.13: Input Parameters

Parameter	Value	Description
$x(n)$	$(x(0) + n \cdot d)\, u(n)$	$(n+1)$th term
d	3	common difference
$x(0) + x(1) + x(2)$	24	sum of the terms
$x(0) \cdot x(1) \cdot x(2)$	440	product of terms

Table 4.14: Parameters

Parameter	**Value**	**Description**
$x(0)$	5	First term
r	2	Common ratio
$y(n)$	315	Sum of $n+1$ terms
$x(n)$	?	Last term

Table 4.15: Input Parameters

parameter	value	description
$x(0)$	$a\left(\frac{1}{b} + \frac{1}{c}\right)$	First Term of given AP
d	(b - a)$\left(\frac{1}{a} + \frac{1}{b} + \frac{1}{c}\right)$	Common Difference of given AP
$x(n)$	$(x(0) + nd)u(n)$	General Term of given AP

Table 4.16: Input Parameter Table

Chapter 5

Contour Integration

5.1 In a potato race, a bucket is placed at the starting point, which is 5 m from the first potato,and the other potatoes are placed 3 m apart in a straight line. There are ten potatoes in the line. A competitor starts from the bucket, picks up the nearest potato, runs back with it, drops it in the bucket, runs back to pick up the next potato, runs to the bucket to drop it in, and she continues in the same way until all the potatoes are in the bucket. What is the total distance the competitor has to run?

(NCERT-Maths 10.5.3.20Q)

Solution:

5.2 Find the sum of the first 15 multiples of 8.

Solution:

PARAMETER	VALUE	DESCRIPTION
$x(0)$	8	First term
d	8	common difference
$x(n)$	$[8+8n]u(n)$	General term of the series

Table 5.1: Parameter Table1

For an AP,

$$X(z) = \frac{x(0)}{1-z^{-1}} + \frac{dz^{-1}}{(1-z^{-1})^2} \tag{5.1}$$

$$\implies X(z) = \frac{8}{1-z^{-1}} + \frac{8z^{-1}}{(1-z^{-1})^2} \tag{5.2}$$

$$= \frac{8}{(1-z^{-1})^2}, \quad |z| > 1 \tag{5.3}$$

$$y(n) = x(n) * u(n) \tag{5.4}$$

$$\implies Y(z) = X(z)\,U(z) \tag{5.5}$$

$$Y(z) = \left(\frac{8}{(1-z^{-1})^2}\right)\left(\frac{1}{1-z^{-1}}\right) \tag{5.6}$$

$$= \frac{8}{(1-z^{-1})^3}, \quad |z| > 1 \tag{5.7}$$

Using Contour Integration to find the inverse Z-transform,

$$y(14) = \frac{1}{2\pi j}\oint_C Y(z)\, z^{13}\, dz \tag{5.8}$$

$$= \frac{1}{2\pi j}\oint_C \frac{8z^{13}}{(1-z^{-1})^3}\, dz \tag{5.9}$$

We can observe that the pole is repeated 3 times and thus $m = 3$,

$$R = \frac{1}{(m-1)!}\lim_{z\to a}\frac{d^{m-1}}{dz^{m-1}}\left((z-a)^m f(z)\right) \tag{5.10}$$

$$= \frac{1}{(2)!}\lim_{z\to 1}\frac{d^2}{dz^2}\left((z-1)^3\frac{8z^{16}}{(z-1)^3}\right) \tag{5.11}$$

$$= 4\lim_{z\to 1}\frac{d^2}{dz^2}(z^{16}) \tag{5.12}$$

$$= 960 \tag{5.13}$$

$$\therefore \boxed{y(14) = 960} \tag{5.14}$$

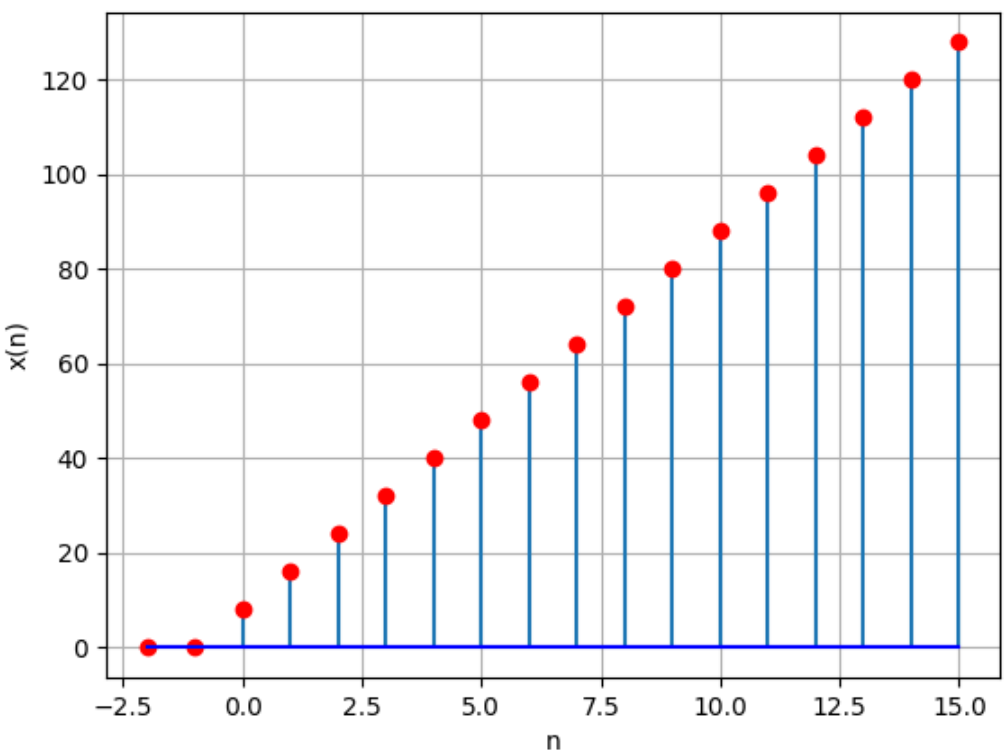

Figure 5.1: Plot of x(n) *vs* n

5.3 If the sum of n terms of an A.P. is $3n^2 + 5n$ and its mth term is 164, find the value of m.

Solution:

$$Y(z) = \sum_{n=0}^{\infty} y(n) z^{-n} \tag{5.15}$$

$$= \frac{2\left(4 - z^{-1}\right)}{\left(1 - z^{-1}\right)^3}, \qquad |z| > 1 \tag{5.16}$$

$$U(z) = \frac{1}{1 - z^{-1}}, \qquad |z| > 1 \tag{5.17}$$

$$X(z) = \frac{Y(z)}{U(z)} \tag{5.18}$$

$$= 2\left(\frac{1}{1 - z^{-1}}\right) + 6\left(\frac{1}{\left(1 - z^{-1}\right)^2}\right) \tag{5.19}$$

$$= \frac{8z^2 - 2z}{(z-1)^2} \tag{5.20}$$

Using Contour Integration to find the inverse Z-transform,

$$x(n) = \frac{1}{2\pi j} \oint_C X(z) z^{n-1} dz \tag{5.21}$$

$$= \frac{1}{2\pi j} \oint_C \frac{\left(8z^{n+1} - 2z^n\right) dz}{(z-1)^2} \tag{5.22}$$

$$= \frac{1}{(m-1)!} \lim_{z \to a} \frac{d^{m-1}}{dz^{m-1}} \left((z-a)^m f(z)\right) \tag{5.23}$$

$$= \lim_{z \to 1} \frac{d}{dz} \left((z-1)^2 \frac{8z^{n+1} - 2z^n}{(z-1)^2}\right) \tag{5.24}$$

$$= \lim_{z \to 1} \left(8(n+1) z^n - 2nz^{n-1}\right) \tag{5.25}$$

$$\implies x(n) = (6n + 8)(u(n)) \tag{5.26}$$

$$164 = (6m + 8)(u(m)) \tag{5.27}$$

$$\implies m = 26 \tag{5.28}$$

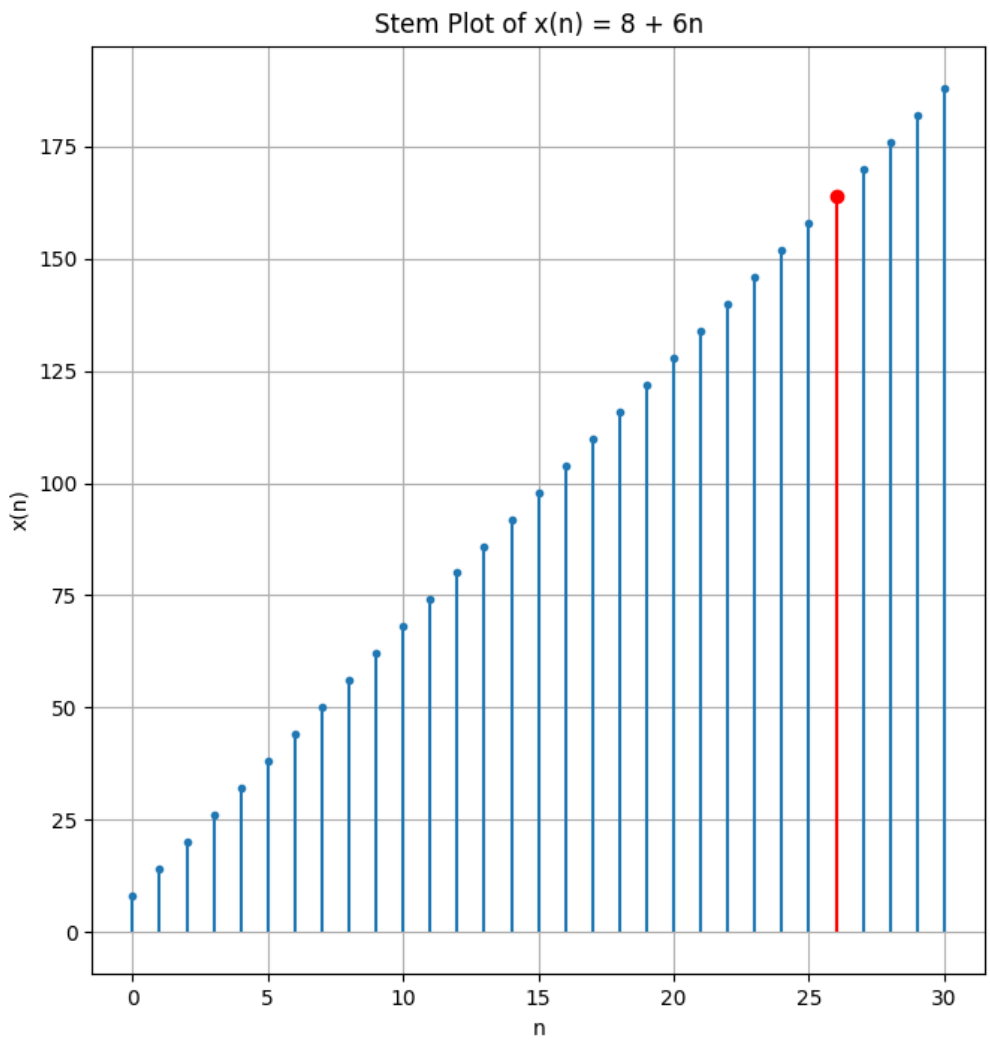

Figure 5.2: Plot of x(n) vs n

Symbol	Remarks
$y\left(n\right)=\left(3n^2+11n+8\right)\left(u\left(n\right)\right)$	Sum of n terms
$x(m-1)$	164
$y\left(n\right)$	$x\left(n\right)*u\left(n\right)$

Table 5.2: Parameters

5.4 Find the sums given below:

(a) $7+\frac{21}{2}+14...+84$

(b) $34+32+30...+10$

(c) $-5+-8+-11...-230$

Solution:

Symbols	Description	Values
d_i	Common Difference for i^{th} AP	3.5
		-2
		-3
$x_i(n)$	n^{th} term for i^{th} Sequence	$(7+\frac{7n}{2})u_{(n)}$
		(34 - 2n)$u_{(n)}$
		$(-5+-3n)u_{(n)}$
$x_i(0)$	First term for i^{th} AP	7
		34
		-5

Table 5.3: Parameters , Descriptions And Values

(a) $7+\frac{21}{2}+14...+84$

$$x_1(n) = (x_1(0) + nd_1)\, u_{(n)} \tag{5.29}$$

$$\implies 84 = 7 + \frac{7n}{2} \tag{5.30}$$

$$\implies n = 22 \tag{5.31}$$

i. z-Transform of $x_1(n)$: Using (B.1.1)

$$X_1(z) = \frac{7z}{z-1} + \frac{7z}{2(z-1)^2}, \quad |z| > |1| \tag{5.32}$$

ii. Z-Transform of $y_1(n)$:

$$y_1(n) = x_1(n) * h(n) \tag{5.33}$$

$$h(n) = u(n) \tag{5.34}$$

$$H(z) = \frac{z}{z-1} \tag{5.35}$$

$$Y_1(z) = X_1(z) * H(z) \tag{5.36}$$

$$= \left(\frac{7z}{z-1} + \frac{7z}{2(z-1)^2}\right)\left(\frac{z}{z-1}\right), \quad |z| > |1| \tag{5.37}$$

iii. Inversion of $Y_1(z)$: Using Contour Integration :

$$y_1(22) = \frac{1}{2\pi j}\oint_C Y(z)\, z^{21}\, dz \tag{5.38}$$

$$\implies = \frac{1}{2\pi j}\oint_C \left(\frac{7z^{23}}{(z-1)^2} + \frac{7z^{23}}{2(z-1)^3}\right) dz \tag{5.39}$$

$$R = \frac{1}{(m-1)!}\lim_{z\to a}\frac{d^{m-1}}{dz^{m-1}}\left((z-a)^m f(z)\right) \tag{5.40}$$

For R_1 , $m = 2$, where m corresponds to number of repeated poles .

$$R_1 = \frac{1}{(1)!} \lim_{z \to 1} \frac{d}{dz} \left((z-1)^2 \frac{7z^{23}}{(z-1)^2} \right) \tag{5.41}$$

$$= 7 \lim_{z \to 1} \frac{d}{dz} (z^{23}) \tag{5.42}$$

$$= 161 \tag{5.43}$$

For R_2 , $m = 3$

$$R_2 = \frac{1}{(2)!} \lim_{z \to 1} \frac{d^2}{dz^2} \left((z-1)^3 \frac{(7z^{13})}{2(z-1)^3} \right) \tag{5.44}$$

$$= \left(\frac{7}{4} \right) \lim_{z \to 1} \frac{d^2}{dz^2} (z^{23}) \tag{5.45}$$

$$= \frac{1771}{2} \tag{5.46}$$

$$R_1 + R_2 = \frac{2093}{2} \tag{5.47}$$

$$\implies y_1(22) = \frac{2093}{2} \tag{5.48}$$

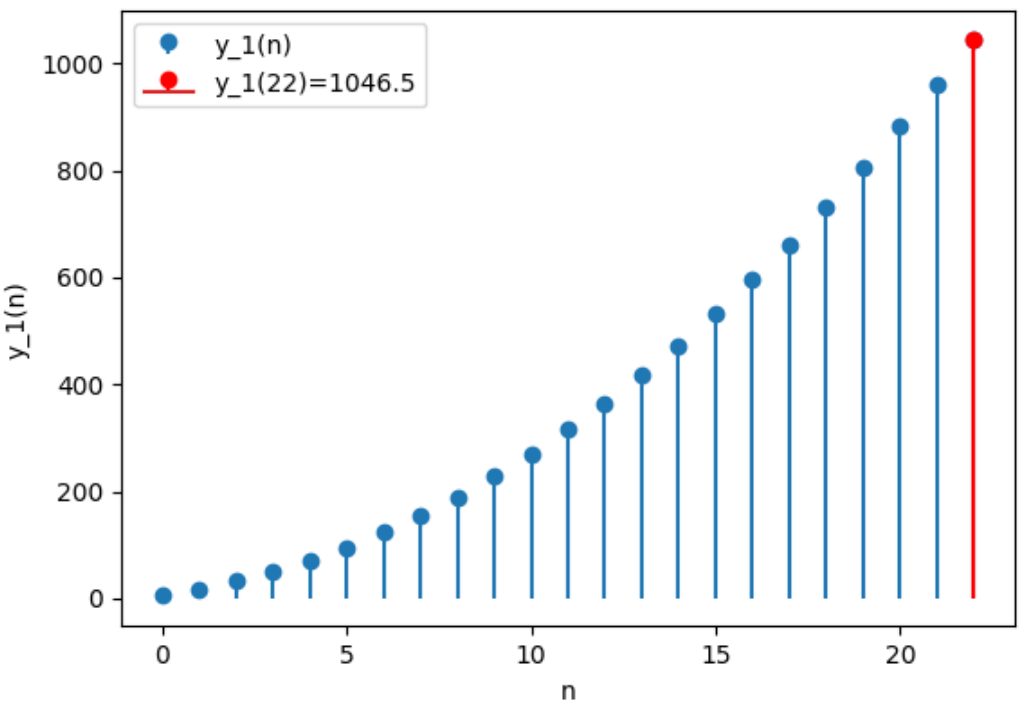

Figure 5.3: $y_1(n)$ vs n

(b) 34 + 32 + 30 ... + 10

$$x_2(n) = (x_2(0) + nd_2)\, u_{(n)} \tag{5.49}$$

$$\implies 10 = 34 - 2n \tag{5.50}$$

$$\implies n = 12 \tag{5.51}$$

i. Z-Transform of $x_2(n)$: Using (B.1.1)

$$X_2(z) = \frac{34z}{z-1} - \frac{2z}{(z-1)^2}, \quad |z| > |1| \tag{5.52}$$

ii. Z-Transform of $y_2(n)$:

$$y_2(n) = x_2(n) * h(n) \tag{5.53}$$

$$h(n) = u(n) \tag{5.54}$$

$$Y_2(z) = X_2(z) * H(z) \tag{5.55}$$

$$= \left(\frac{34z}{(z-1)^1} - \frac{2z}{(z-1)^2}\right)\left(\frac{z}{z-1}\right), \quad |z| > |1| \tag{5.56}$$

iii. Inversion of $Y_2(z)$: Using Contour Integration :

$$y_2(12) = \frac{1}{2\pi j}\oint_C Y(z)\, z^{11}\, dz \tag{5.57}$$

$$\implies = \frac{1}{2\pi j}\oint_C \left(\frac{34z^{13}}{(z-1)^2} - \frac{2z^{13}}{(z-1)^3}\right)\, dz \tag{5.58}$$

Using (5.40) For R_1 , $m = 2$:

$$R_1 = \frac{1}{(1)!}\lim_{z\to 1}\frac{d}{dz}\left((z-1)^2\frac{34z^{13}}{(z-1)^2}\right) \tag{5.59}$$

$$= 34\lim_{z\to 1}\frac{d}{dz}(z^{13}) \tag{5.60}$$

$$= 442 \tag{5.61}$$

For R_2 , $m = 3$:

$$R_2 = \frac{1}{(2)!} \lim_{z \to 1} \frac{d^2}{dz^2} \left((z-1)^3 \frac{(-2z^{13})}{(z-1)^3} \right) \tag{5.62}$$

$$= -\lim_{z \to 1} \frac{d^2}{dz^2} (z^{13}) \tag{5.63}$$

$$= -156 \tag{5.64}$$

$$R_1 + R_2 = 286 \tag{5.65}$$

$$\implies y_2(12) = 286 \tag{5.66}$$

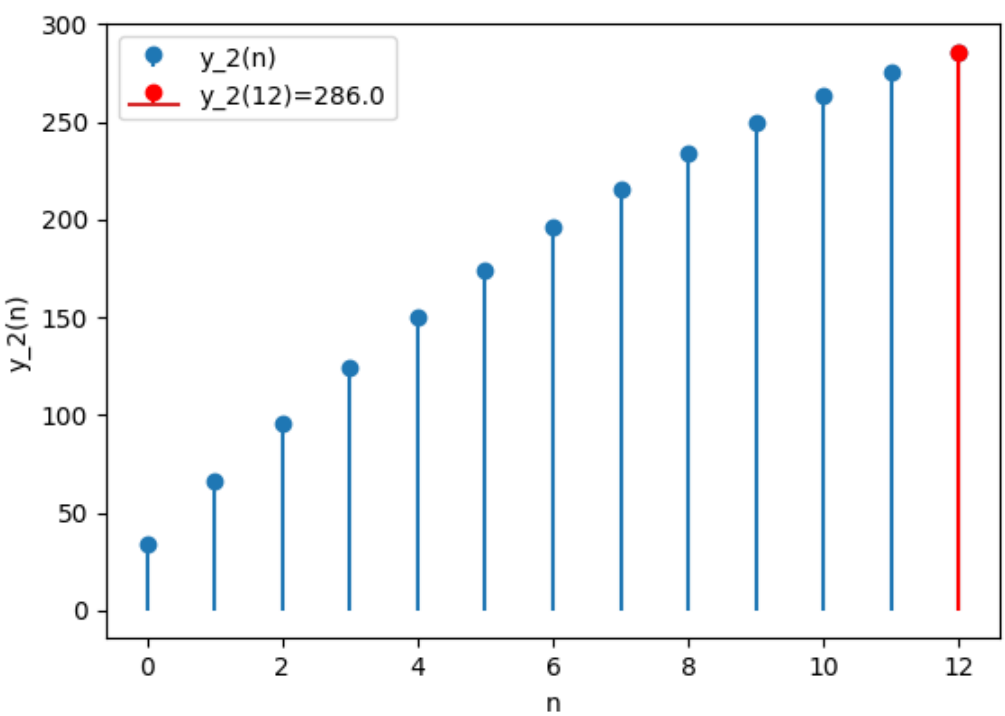

Figure 5.4: $y_2\,(n)$ vs n

(c) -5 + -8 + -11 ... -230

$$x_3(n) = (x_3(0) - 3n)\, u_{(n)} \tag{5.67}$$

$$\implies -230 = -5 - 3n \tag{5.68}$$

$$\implies n = 75 \tag{5.69}$$

i. Z-Transform of $x_3(n)$: Using (B.1.1)

$$X_3(z) = \frac{-5z}{(z-1)^1} - \frac{3z}{(z-1)^2}, \quad |z| > |1| \tag{5.70}$$

ii. Z-Transform of $y_3(n)$:

$$y_3(n) = x_3(n) * h(n) \tag{5.71}$$

$$h(n) = u(n) \tag{5.72}$$

$$Y_3(z) = X_3(z) * H(z) \tag{5.73}$$

$$= \left(\frac{-5z}{(z-1)^1} - \frac{3z}{(z-1)^2}\right)\left(\frac{z}{z-1}\right), \quad |z| > |1| \tag{5.74}$$

iii. Inversion of $Y_3(z)$: Using Contour Integration :

$$y_1(75) = \frac{1}{2\pi j}\oint_C Y(z)\, z^{74}\, dz \tag{5.75}$$

$$\implies = \frac{1}{2\pi j}\oint_C \left(\frac{-5z^{76}}{(z-1)^2} - \frac{3z^{76}}{(z-1)^3}\right)\, dz \tag{5.76}$$

Using (5.40) For R_1 , $m = 2$:

$$R_1 = \frac{1}{(1)!} \lim_{z \to 1} \frac{d}{dz} \left((z-1)^2 \frac{-5z^{76}}{(z-1)^2} \right) \tag{5.77}$$

$$= -5 \lim_{z \to 1} \frac{d}{dz} (z^{76}) \tag{5.78}$$

$$= -380 \tag{5.79}$$

For R_2 , $m = 3$:

$$R_2 = \frac{1}{(2)!} \lim_{z \to 1} \frac{d^2}{dz^2} \left((z-1)^3 \frac{3z^{76}}{(z-1)^3} \right) \tag{5.80}$$

$$= 1.5 \lim_{z \to 1} \frac{d^2}{dz^2} (z^{76}) \tag{5.81}$$

$$= -8550 \tag{5.82}$$

$$R_1 + R_2 = -8930 \tag{5.83}$$

$$\implies y_3(75) = -8930 \tag{5.84}$$

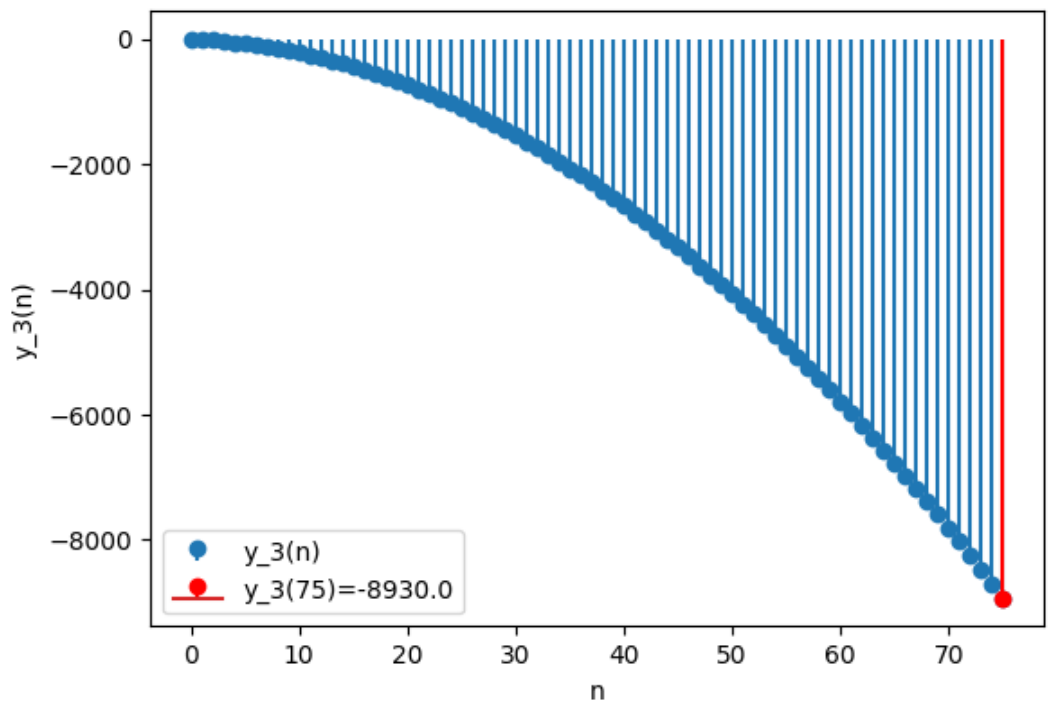

Figure 5.5: $y_3\,(n)$ vs n

5.5 Show that a_0 , a_1 , a_2 , . . ., a_n , . . . form an AP where an is defined as below :

(a) $a_n = (3 + 4n)$

(b) $a_n = (9 - 5n)$

Also find the sum of the first 15 terms in each case. **Solution:**

Parameter	Description	Value
$x_i(n)$	i^{th}Discrete signal	$(3+4n)u(n)$
		$(9-5n)u(n)$
$x_i(0)$	First term of i^{th}AP	3
		9
d_i	common difference of i^{th}AP	4
		-5

Table 5.4: Given parameters

(a) From equation (B.10.6)

$$X(z) = \frac{3}{1-z^{-1}} + \frac{4.z^{-1}}{(1-z^{-1})^2}; |z| > 1 \tag{5.85}$$

$$\because y(n) = x(n) * u(n) \tag{5.86}$$

$$Y(z) = X(z)U(z) \tag{5.87}$$

$$= \left[\frac{3}{(1-z^{-1})^2} + \frac{4z^{-1}}{(1-z^{-1})^3}\right] \tag{5.88}$$

Using contour integration for inverse Z transformation,

$$y(14) = \frac{1}{2\pi j}\int Y(z)z^{13}dz \tag{5.89}$$

$$= \frac{1}{2\pi j}\int \frac{3.z^{15}}{(z-1)^2}dz + \frac{1}{2\pi j}\int \frac{4.z^{15}}{(z-1)^3}dz \tag{5.90}$$

$$\because R = \frac{1}{(m-1)!}\lim_{z\to a}\frac{d^{m-1}}{dz^{m-1}}\left((z-a)^m f(z)\right) \tag{5.91}$$

$$R_1 = \frac{1}{1!}\lim_{z\to 1}\frac{d}{dz}\left((z-1)^2.\frac{3.z^{15}}{(z-1)^2}\right) \tag{5.92}$$

$$= 45 \tag{5.93}$$

$$R_2 = \frac{1}{2!}\lim_{z\to 1}\frac{d^2}{dz^2}\left((z-1)^3.\frac{4.z^{15}}{(z-1)^3}\right) \tag{5.94}$$

$$= 420 \tag{5.95}$$

$$\implies y(14) = R_1 + R_2 \tag{5.96}$$

$$= 465 \tag{5.97}$$

(b) From equation (B.10.6)

$$X(z) = \frac{9}{1-z^{-1}} - \frac{5.z^{-1}}{(1-z^{-1})^2}; |z| > 1 \tag{5.98}$$

$$\because y(n) = x(n) * u(n) \tag{5.99}$$

$$Y(z) = X(z)U(z) \tag{5.100}$$

$$= \left[\frac{9}{(1-z^{-1})^2} - \frac{5z^{-1}}{(1-z^{-1})^3}\right] \tag{5.101}$$

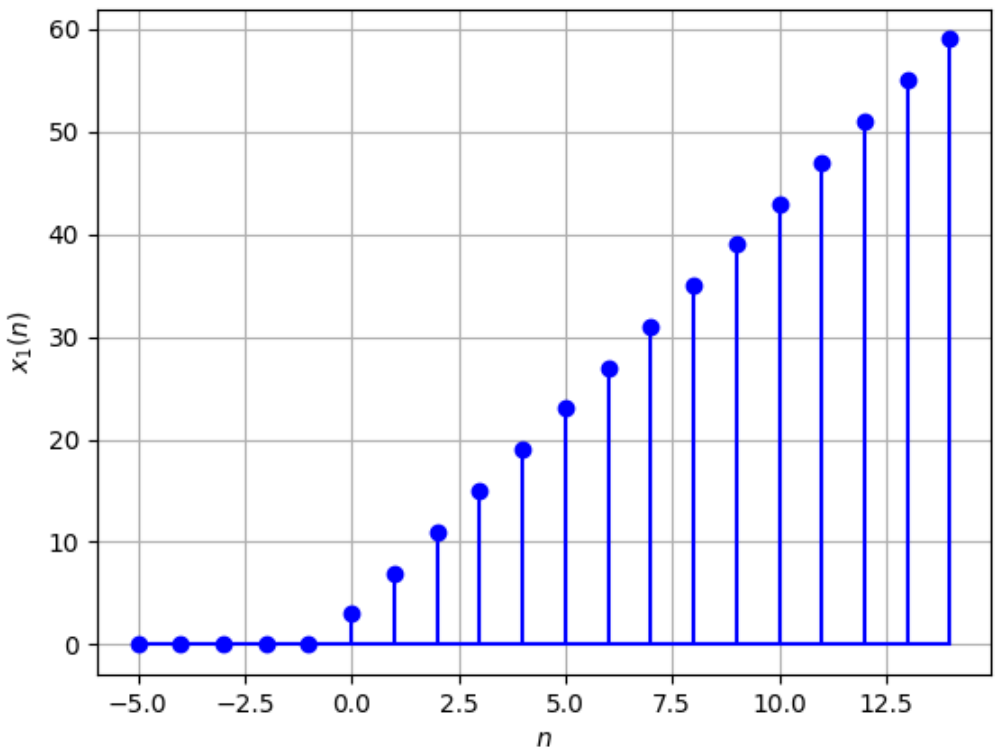

Figure 5.6: $x_1(n) = (3 + 4n)u(n)$

Using contour integration for inverse Z transformation,

$$y(14) = \frac{1}{2\pi j}\int Y(z)z^{13}dz \tag{5.102}$$

$$= \frac{1}{2\pi j}\int \frac{9.z^{15}}{(z-1)^2}dz - \frac{1}{2\pi j}\int \frac{5.z^{15}}{(z-1)^3}dz \tag{5.103}$$

$$\because R = \frac{1}{(m-1)!}\lim_{z\to a}\frac{d^{m-1}}{dz^{m-1}}\left((z-a)^m f(z)\right) \tag{5.104}$$

$$R_1 = \frac{1}{1!}\lim_{z\to 1}\frac{d}{dz}\left((z-1)^2.\frac{9.z^{15}}{(z-1)^2}\right) \tag{5.105}$$

$$= 135 \tag{5.106}$$

$$R_2 = \frac{1}{2!}\lim_{z\to 1}\frac{d^2}{dz^2}\left((z-1)^3.\frac{5.z^{15}}{(z-1)^3}\right) \tag{5.107}$$

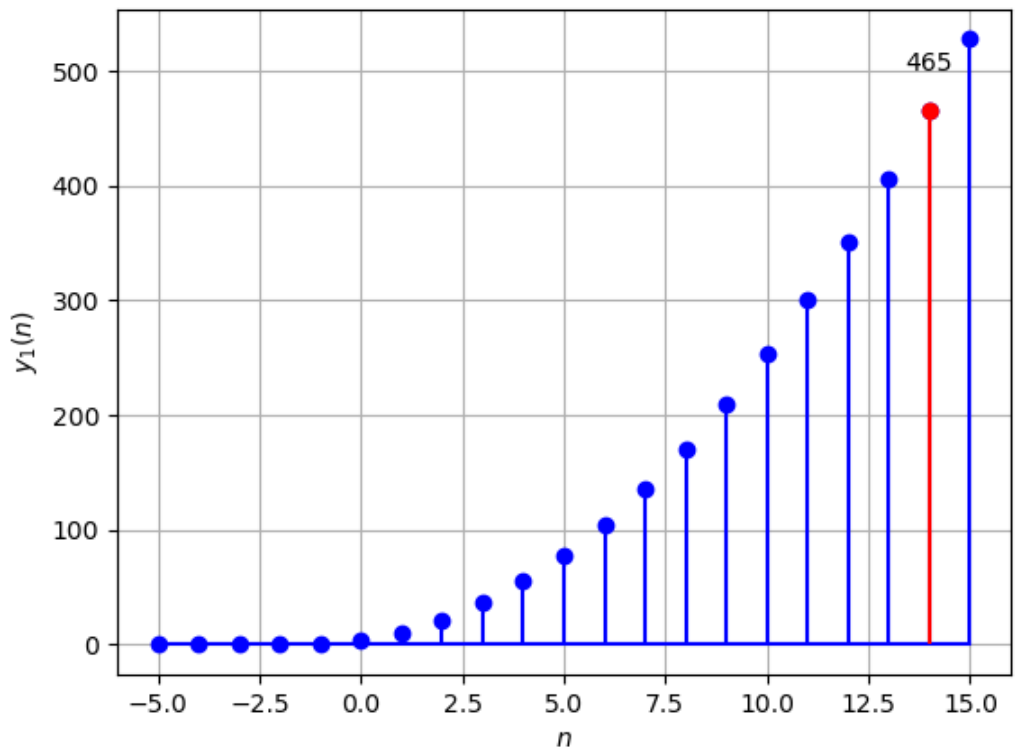

Figure 5.7: $x_1(n) = (2n^2 + 5n + 3)u(n)$

5.6 If the sum of n terms of an AP is $(pn + qn^2)$, where p and q are constants, find the common difference. **Solution:**

Symbol	**Value**	**Description**
$y(n)$	$(pn + qn^2)$	Sum of n terms
$x(n)$		n^{th} term of AP
d	$x(n+1) - x(n)$	Common Difference

Table 5.5: Given Parameters

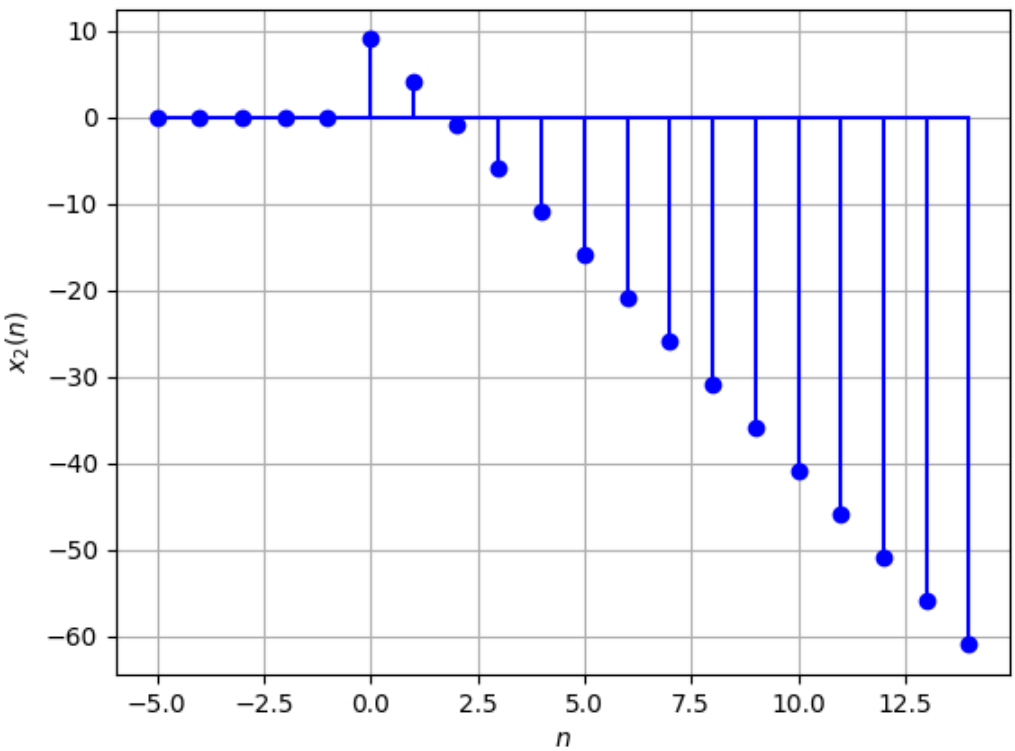

Figure 5.8: $x_2(n) = (9 - 5n)u(n)$

Sum of n terms, as a discrete signal:

$$y(n) = (pn + qn^2)u(n) \tag{5.111}$$

Taking the Z-Transform,

(a) $\mathcal{Z}\{u(n)\}$

$$u(n) \xleftrightarrow{z} \frac{1}{1 - z^{-1}}\{|z| > 1\} \tag{5.112}$$

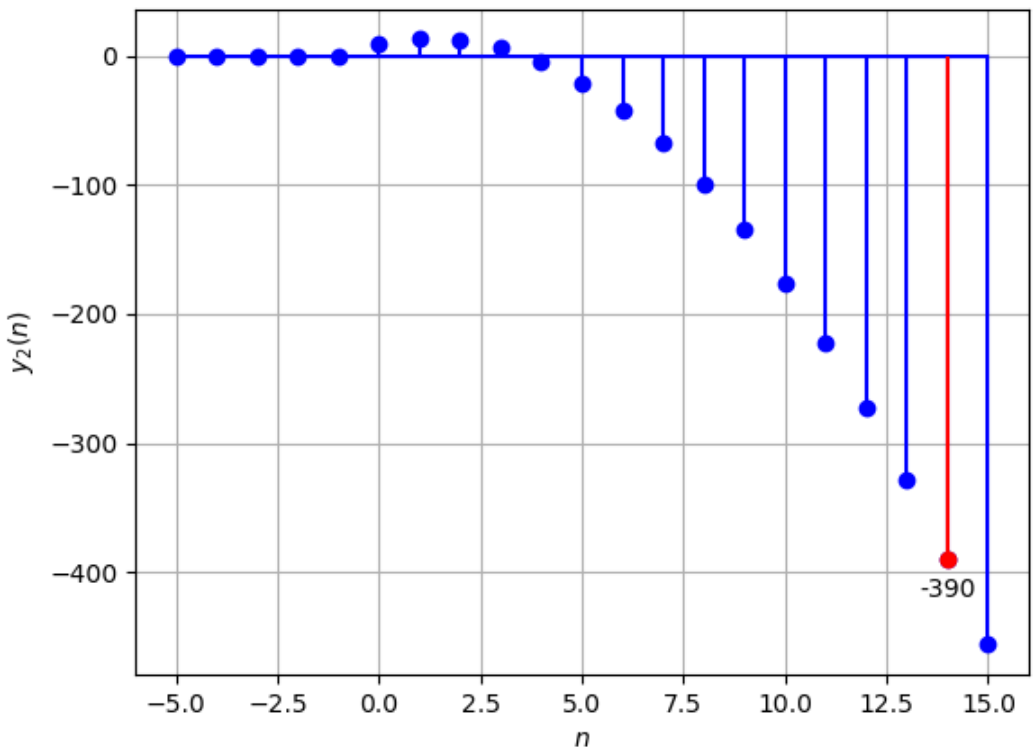

Figure 5.9: $x_2(n) = (-5n^2 + 13n + 18)u(n)$

(b) $\mathcal{Z}\{nu(n)\}$

$$nu(n) \overset{\mathcal{Z}}{\longleftrightarrow} \frac{z^{-1}}{(1-z^{-1})^2} \{|z| > 1\} \tag{5.113}$$

(c) $\mathcal{Z}\{n^2u(n)\}$

$$n^2u(n) \overset{\mathcal{Z}}{\longleftrightarrow} \frac{z^{-1}(1+z^{-1})}{(1-z^{-1})^3} \{|z| > 1\} \tag{5.114}$$

Taking the Z-Transform of (5.111) using (5.113) and (5.114)

$$Y(z) = p\left(\frac{z^{-1}}{(1-z^{-1})^2}\right) + q\left(\frac{z^{-1}(1+z^{-1})}{(1-z^{-1})^3}\right) \tag{5.115}$$

Now,

$$y(n) = x(n) * u(n) \tag{5.116}$$

$$\implies Y(z) = X(z)U(z) \tag{5.117}$$

$$\implies X(z) = \frac{Y(z)}{U(z)} \tag{5.118}$$

Using (5.112) in (5.118),

$$X(z) = p\left(\frac{z^{-1}}{(1-z^{-1})}\right) + q\left(\frac{z^{-1}(1+z^{-1})}{(1-z^{-1})^2}\right) \tag{5.119}$$

Using contour integration for inverse Z-Transform:

$$x(n) = \frac{1}{2\pi j}\oint_C X(z)z^{n-1}dz \tag{5.120}$$

$$= \frac{1}{2\pi j}\oint_C \left[p\left(\frac{z^{-1}}{(1-z^{-1})}\right) + q\left(\frac{z^{-1}(1+z^{-1})}{(1-z^{-1})^2}\right)\right] z^{n-1}dz \tag{5.121}$$

Calculating the residues R_1 and R_2 at pole $z = 1$:

$$R_1 = \frac{1}{0!} \lim_{z \to 1} (z-1) \left(p \left(\frac{z^{-1}}{1 - z^{-1}} \right) \right) z^{n-1} \tag{5.122}$$

$$= p \tag{5.123}$$

$$R_2 = \frac{1}{1!} \lim_{z \to 1} \frac{d}{dz} \left((z-1)^2 q \left(\frac{z^{-1}(1 + z^{-1})}{(1 - z^{-1})^2} \right) \right) z^{n-1} \tag{5.124}$$

$$= q \lim_{z \to 1} \frac{d}{dz} \left(z^n + z^{n-1} \right) \tag{5.125}$$

$$= q(2n - 1) \tag{5.126}$$

$$\implies x(n) = R_1 + R_2 \tag{5.127}$$

$$= p + q(2n - 1) \tag{5.128}$$

Writing x(n) as a discrete signal we get:

$$x(n) = (p - q)u(n) + 2qnu(n) \tag{5.129}$$

To simplify, use $n = 0$:

$$y(0) = x(0) \tag{5.130}$$

$$\implies 0 = (p - q)u(0) + 2q(0)u(0) \tag{5.131}$$

$$\implies p = q \tag{5.132}$$

$\therefore$ (5.129) an be written as:

$$x(n) = 2qnu(n) \tag{5.133}$$

Common difference is given by:

$$d = x(n+1) - x(n) \tag{5.134}$$

$$= 2q \tag{5.135}$$

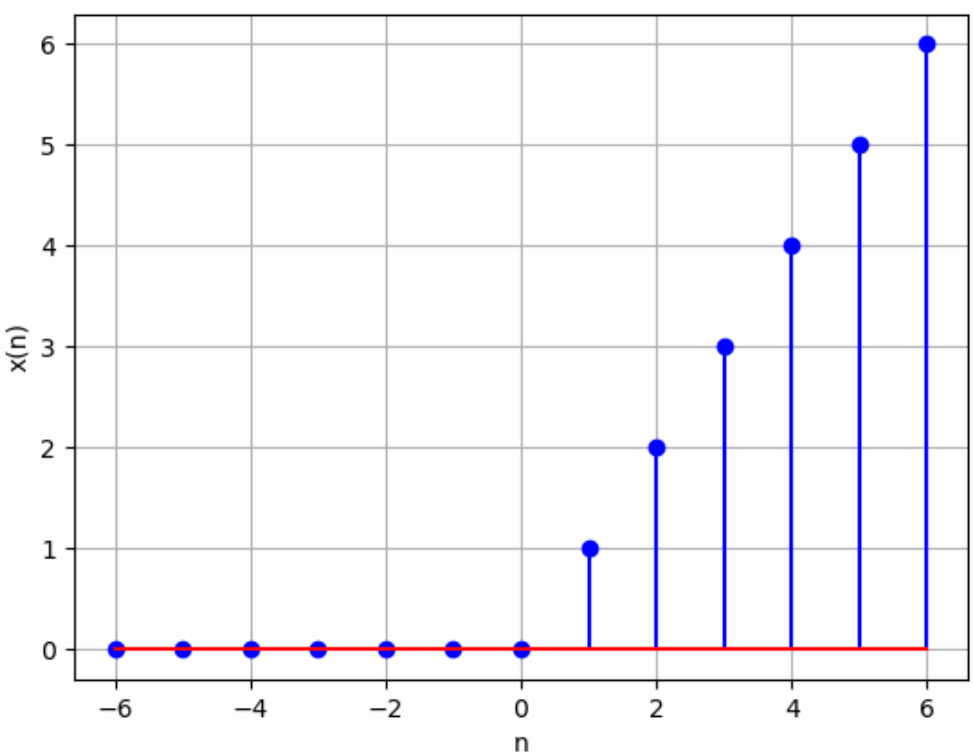

Figure 5.10: Plot of x(n) vs n for $p = q = 0.5$

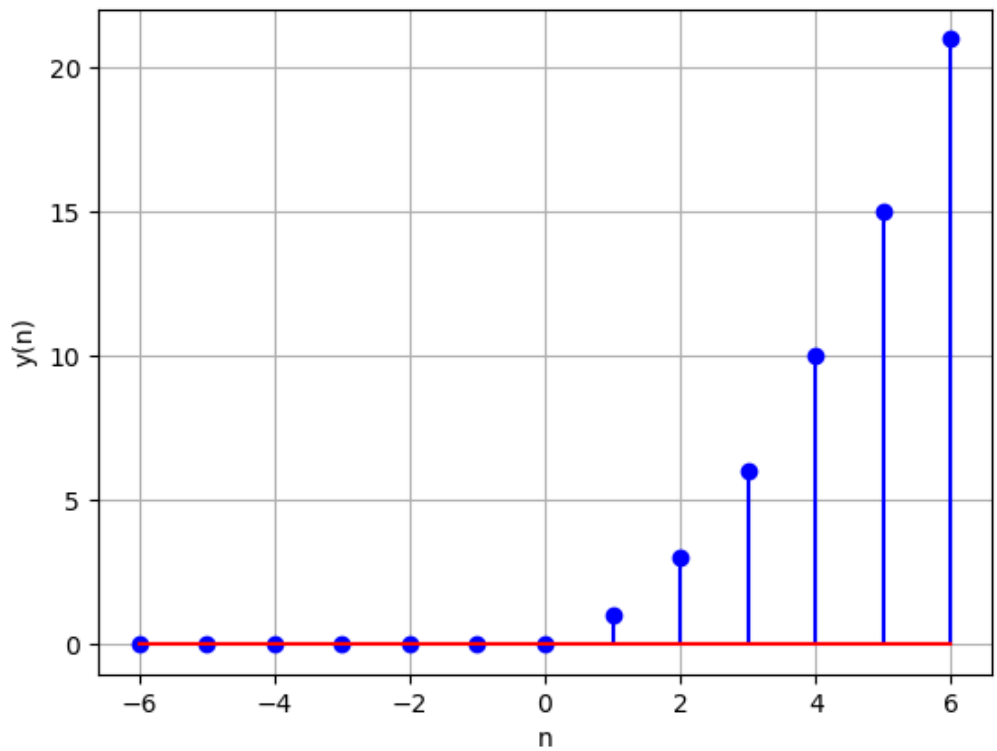

Figure 5.11: Plot of y(n) vs n for $p = q = 0.5$

5.7 Find the sum of the first 40 positive integers divisible by 6

Solution:

Parameter	Description	Value
x(0)	First Term	6
d	Common Difference	6

Table 5.6: Parameter Table 10.5.3.12

$$x(n) = (6+6n)(u(n)) \tag{5.136}$$

$$\implies X(z) = \frac{6}{1-z^{-1}} + \frac{6z^{-1}}{(1-z^{-1})^2} \quad \text{(B.10.6)} \tag{5.137}$$

$$\implies X(z) = \frac{6}{(1-z^{-1})^2}, \quad |z| > 1 \tag{5.138}$$

$$y(n) = x(n) * u(n) \tag{5.139}$$

$$\implies Y(z) = X(z)\,U(z) \tag{5.140}$$

$$= \frac{6}{(1-z^{-1})^3}, \quad |z| > 1 \tag{5.141}$$

Using contour integration to find the inverse Z-transform:

$$\implies y(39) = \frac{1}{2\pi j}\oint_C Y(z)\ z^{38}\,dz \tag{5.142}$$

$$= \frac{1}{2\pi j}\oint_C \frac{6z^{41}}{(z-1)^3}\,dz \tag{5.143}$$

We can observe that there is only a three times repeated pole at z=1,

$$\implies R = \frac{1}{(m-1)!}\lim_{z\to a}\frac{d^{m-1}}{dz^{m-1}}\left((z-a)^m f(z)\right) \tag{5.144}$$

$$= \frac{1}{(2)!} \lim_{z \to 1} \frac{d^2}{dz^2} \left((z-1)^3 \frac{6z^{41}}{(z-1)^3} \right) \tag{5.145}$$

$$= 3 \lim_{z \to 1} \frac{d^2}{dz^2} \left(z^{41} \right) \tag{5.146}$$

$$= 4920 \tag{5.147}$$

$$\therefore \boxed{y(39) = 4920} \tag{5.148}$$

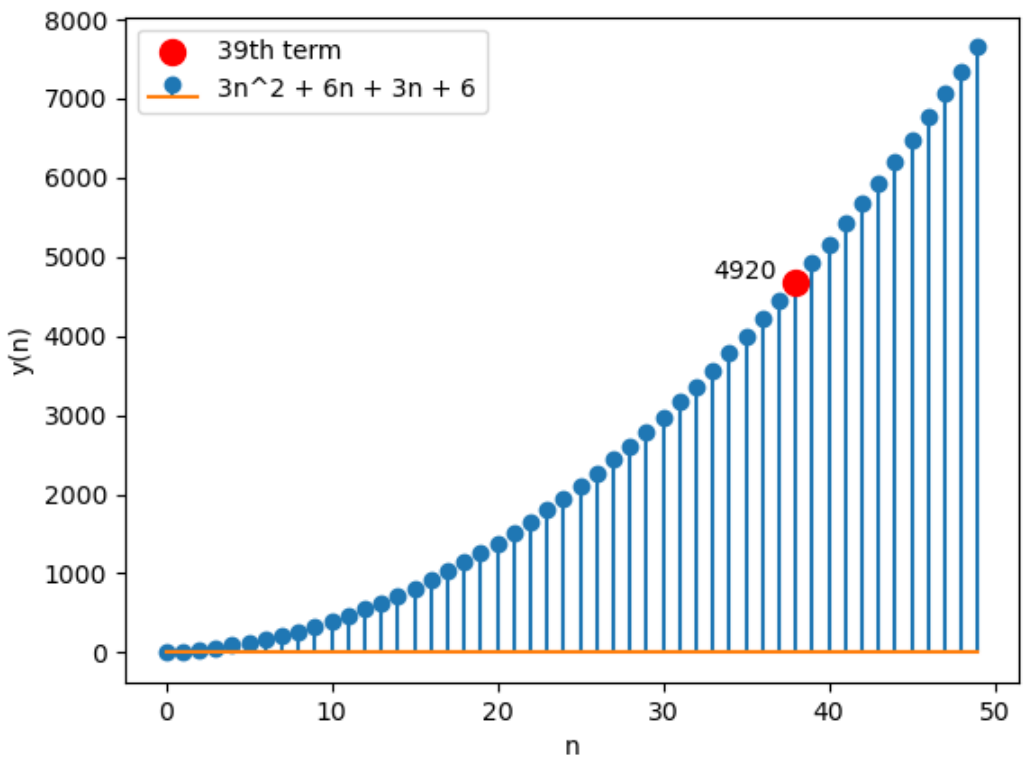

Figure 5.12: Plot of y(n) vs n

5.8 If the sum of certain number of terms in a AP 25,22,19,... is 116. Find the last term.

Solution:

Symbol	**Value**	**Description**
$x(0)$	25	first term of AP
d	-3	common difference
$x(n)$	$(25-3n)u(n)$	n-th term of AP
$y(n)$	116	sum of terms

Table 5.7: Input Parameters

$$x(n) = (25-3n)u(n) \tag{5.149}$$

Applying Z transform:

$$x(z) = \frac{25}{1-z^{-1}} - \frac{3z^{-1}}{(1-z^{-1})^2} \tag{5.150}$$

$$= \frac{25-28z^{-1}}{(1-z^{-1})^2} \tag{5.151}$$

Region of Convergence or R.O.C :

$$|z| > 1 \tag{5.152}$$

For AP, the sum of first n+1 terms can be written as :

$$y(n) = x(n) * u(n) \tag{5.153}$$

Applying Z transform on both sides

$$Y(z) = X(z)U(z) \tag{5.154}$$

$$= \frac{25}{(1-z^{-1})^2} - \frac{3z^{-1}}{(1-z^{-1})^3} \tag{5.155}$$

Using contour integration to find inverse Z transform:

$$y(n) = \frac{1}{2\pi j} \oint_C Y(z) z^{n-1} dz \tag{5.156}$$

$$= \frac{1}{2\pi j} \oint_C \left[\frac{25}{(1-z^{-1})^2} - \frac{3z^{-1}}{(1-z^{-1})^3} \right] z^{n-1}\, dz \tag{5.157}$$

The sum of the terms of the sequence is computed using the residue theorem, expressed as R_i, which represents the residue of the Z-transform at $z = 1$ for the expression $Y(z)$.

$$R_i = R_1 + R_2 \tag{5.158}$$

R_1 and R_2 are residues calculated at the poles of the Z-transform.

$$R_1 = \frac{1}{(2-1)!} \left. \frac{d(25z^{n+1})}{dz} \right|_{z=1} \tag{5.159}$$

$$= 25(n+1) \tag{5.160}$$

$$R_2 = \frac{1}{(3-1)!} \left. \frac{d^2(-3z^{n+1})}{dz^2} \right|_{z=1} \tag{5.161}$$

$$= \frac{-3}{2}(n+1)(n) \tag{5.162}$$

The sum of terms is given by R_i:

$$25(n+1) + \frac{-3}{2}n(n+1) = 116 \tag{5.163}$$

Solving the equation gives :

$$n = 7 \tag{5.164}$$

$$n = 8.667 \tag{5.165}$$

Since n can take only integer values, $n = 8.667$ is rejected. Upon substituting the value of n in equation (5.149):

$$x(7) = 4 \tag{5.166}$$

Hence the last term of the given AP is 4.

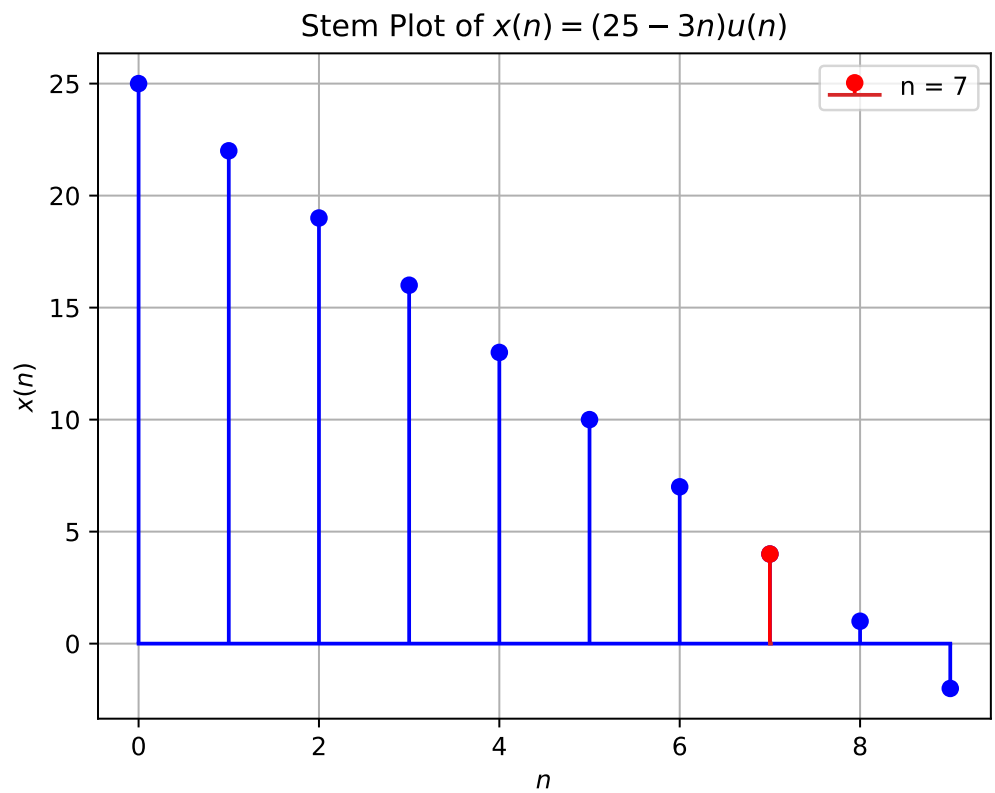

5.9 The first and the last terms of an AP are 17 and 350 respectively. If the common difference is 9, how many terms are there and what is their sum?

Solution:

$$x(n) = (x(0) + nd)u(n) \tag{5.167}$$

$$x(l) = (17 + 9l)u(l) \tag{5.168}$$

Thus,

$$l = 37 \tag{5.169}$$

Parameters in expression		
Symbol	Description	Value
$x(n)$	n^{th} term of series	
$x(l)$	Last(l^{th}) term of series	350
$x(0)$	Starting (0th) term of series	17
d	Common difference of AP	9

Table 5.8: Parameters

Using (B.10.6),

$$X(z) = \frac{(17 - 8z^{-1})}{(1 - z^{-1})^2}, \quad |z| > |1| \tag{5.170}$$

$$y(n) = x(n) * u(n) \tag{5.171}$$

$$\implies Y(z) = X(z)U(z) \tag{5.172}$$

$$= \frac{(17 - 8z^{-1})}{(1 - z^{-1})^3} \tag{5.173}$$

Using contour integral to find Z transform, we get

$$y(37) = \frac{1}{2\pi j} \oint_C Y(z) z^{36} dz \tag{5.174}$$

$$= \frac{1}{2\pi j} \oint_C \frac{(17 - 8z^{-1})}{(1 - z^{-1})^3} z^{36} dz \tag{5.175}$$

Now, using Cauchy's residual theorem and observing the fact that 3 repeated poles

exist at z = 1,

$$R = \frac{1}{(k-1)!} \lim_{z \to c} \frac{d^{k-1}}{dz^{k-1}} ((z-c)^k f(z)) \tag{5.176}$$

$$= \frac{1}{2!} \lim_{z \to 1} \frac{d^{k-1}}{dz^{k-1}} ((z-1)^3 \frac{(17-8z^{-1})}{(1-z^{-1})^3} z^{36}) \tag{5.177}$$

$$= \frac{1}{2} \lim_{z \to 1} \frac{d^2}{dz^2} (17z^{39} - 8z^{38}) \tag{5.178}$$

$$= 6973 \tag{5.179}$$

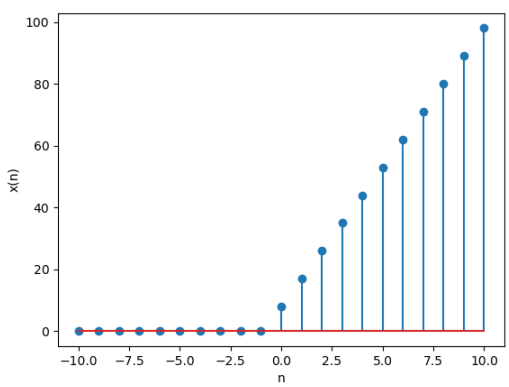

Figure 5.13: Stem Plot of $x(n)$ v/s n

5.10 A small terrace at a football ground comprises of 15 steps each of which is 50 m long and built of solid concrete.Each step has a rise of 1/4 m and a tread of 1/2 m. Calculate the total volume of concrete required to build the terrace. [Hint: Volume of concrete required to build the first step=

$$V = \frac{1}{4} \cdot \frac{1}{2} \cdot 50 \tag{5.180}$$

Solution: here

parameter	**description**	**value**
$x(0)$	first term	6.25
d	common difference	6.25
n	no of terms -1	14
$x(n)$	volume of $(n+1)$th step	$(6.25 + 6.25n)\, u(n)$

Table 5.9: formula parameters

$$X(z) = \frac{x(0)}{1 - z^{-1}} + \frac{dz^{-1}}{(1 - z^{-1})^2} \qquad |z| > |1| \tag{5.181}$$

$$\implies X(z) = \left(\frac{6.25}{(1 - z^{-1})^2}\right) \quad |z| > |1| \tag{5.182}$$

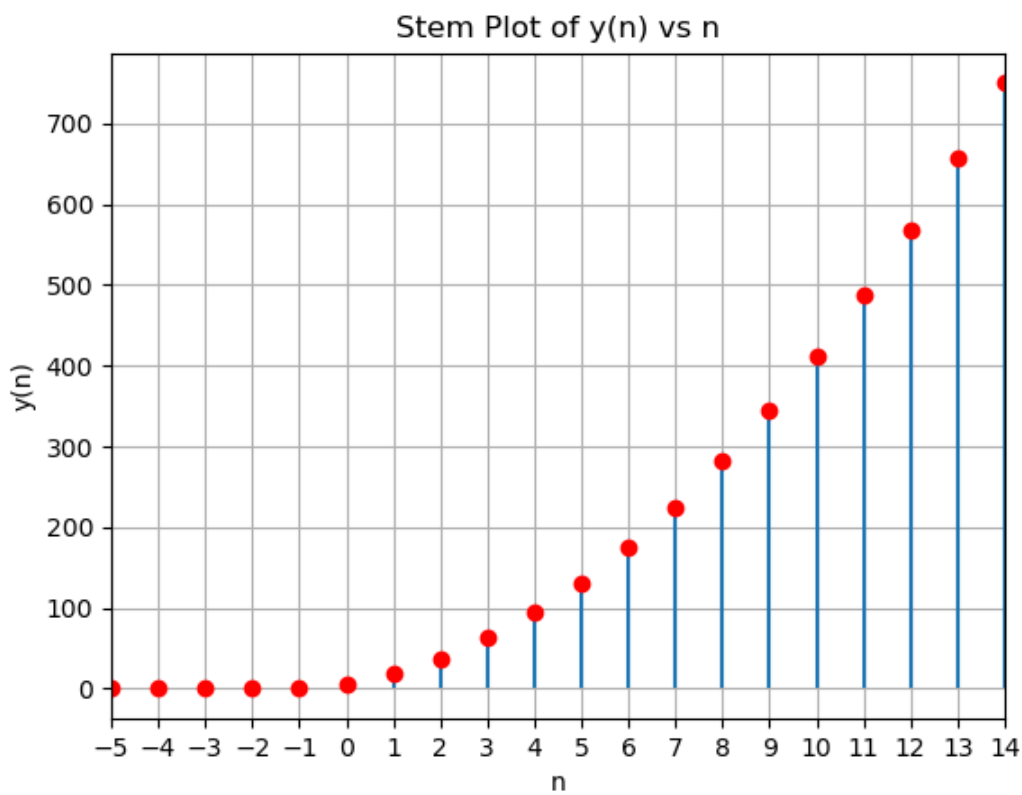

Figure 5.14: plot y(n) vs n

$$y(n) = x(n) * u(n) \tag{5.183}$$

$$\implies Y(z) = X(z)\,U(z) \tag{5.184}$$

$$U(z) = \frac{1}{1-z^{-1}} \quad |z| > |1| \tag{5.185}$$

$$Y(z) = \left(\frac{6.25}{1-z^{-1}} + \frac{6.25z^{-1}}{(1-z^{-1})^2}\right)\left(\frac{1}{1-z^{-1}}\right) \quad |z| > |1| \tag{5.186}$$

$$Y(z) = \frac{6.25z^3}{(z-1)^3} \quad |z| > |1| \tag{5.187}$$

contour integration to find inverse z transform

$$y(14) = \frac{1}{2\pi j}\oint_c Y(z)\, z^{13} dz \tag{5.188}$$

$$= \frac{1}{2\pi j}\oint_c \frac{6.25z^{16}}{(z-1)^3} \tag{5.189}$$

pole at 1 repeated 3 times

$$\implies m = 3 \tag{5.190}$$

$$R = \frac{1}{(m-1)!}\lim_{z\to a}\frac{d^{m-1}}{dz^{m-1}}\left((z-a)^m f(z)\right) \tag{5.191}$$

$$\implies y(14) = \frac{1}{(2!)}\lim_{z\to 1}\frac{d^2}{dz^2}\left((z-1)^3\frac{6.25z^{16}}{(z-1)^3}\right) \tag{5.192}$$

$$= 3.125\lim_{z\to 1}\frac{d^2}{dz^2}\left(z^{16}\right) \tag{5.193}$$

$$y(14) = 750 \tag{5.194}$$

5.11 Given a GP with a = 729 and 7th term 64, find S_7.

Solution:

Parameter	**Description**	**Value**
x(0)	First Term	729
r	Common Ratio	
x(n)	$(n+1)^{th}$ Term	$x(0)\,r^n u(n)$
x(6)	7th Term	64
y(k)	Sum of first $(k+1)$ terms	

Table 5.10: Parameter Table

from Table 5.10 :

$$x(6) = x(0)\,r^6 \tag{5.195}$$

$$\implies 64 = 729r^6 \tag{5.196}$$

$$\therefore r = \frac{2}{3} \tag{5.197}$$

using Table 5.10 and equation (5.197)

$$X(z) = \frac{729}{1 - \frac{2}{3}z^{-1}}, |z| > \frac{2}{3} \tag{5.198}$$

using Table 5.10 and equation (5.198)

$$Y(z) = \frac{729}{\left(1-\frac{2}{3}z^{-1}\right)\left(1-z^{-1}\right)} \tag{5.199}$$

$$= 2187\left(\frac{1}{1-z^{-1}} - \frac{\frac{2}{3}}{1-\frac{2}{3}z^{-1}}\right), |z| > 1 \tag{5.200}$$

Using contour integration for inverse z transform,

$$y(6) = \frac{1}{2\pi j}\oint Y(z)\, z^5 dz \tag{5.201}$$

Using equation (5.200) in (5.201) :

$$y(6) = \frac{1}{2\pi j}\left(\oint \frac{2187z^6}{z-1}dz - \oint \frac{1458z^6}{z-\frac{2}{3}}dz\right) \tag{5.202}$$

$$\frac{1}{2\pi j}\left(\oint \frac{2187z^6}{z-1}dz\right) = 2187 \tag{5.203}$$

$$\frac{1}{2\pi j}\left(\oint \frac{1458z^6}{z-\frac{2}{3}}dz\right) = 128 \tag{5.204}$$

using equations (5.203) and (5.204) in (5.202):

$$y(6) = 2187 - 128 \tag{5.205}$$

$$= 2059 \tag{5.206}$$

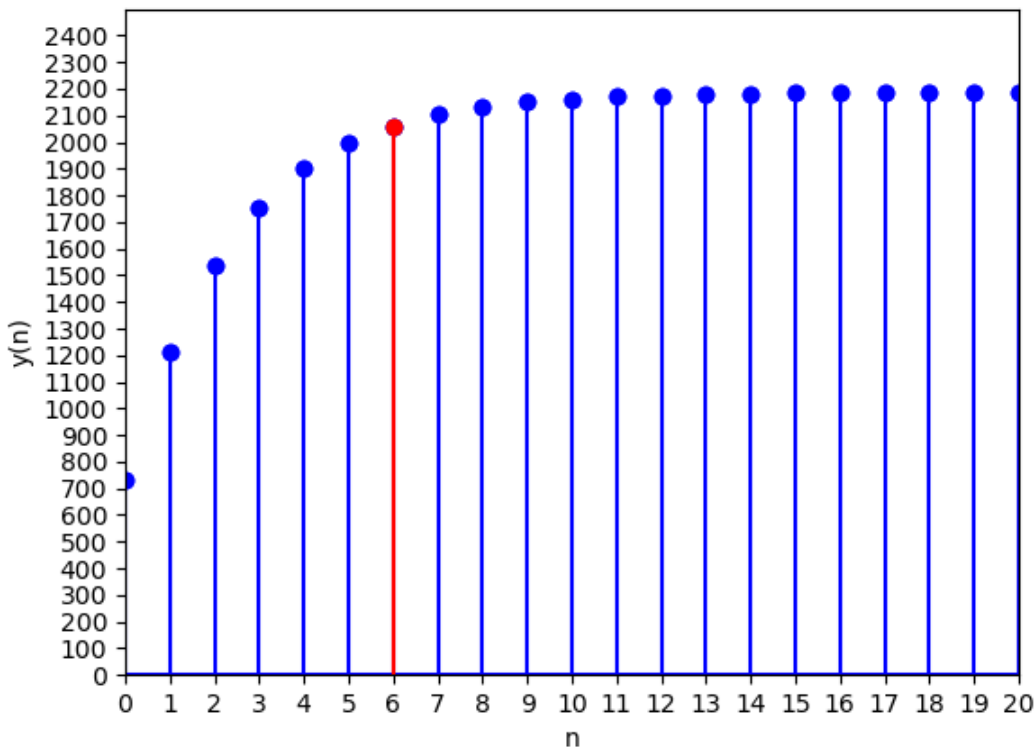

Figure 5.15: Plot of $y\,(n)$

5.12 Find the sum of all natural numbers lying between 100 and 1000, which are multiples of 5.

Solution:

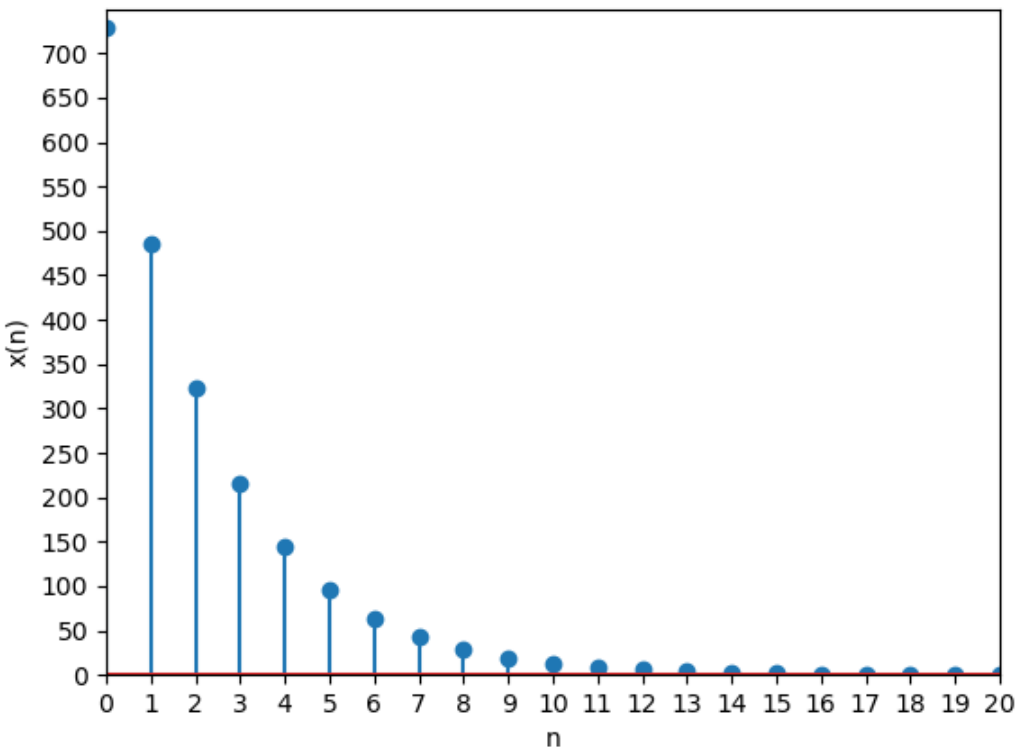

Figure 5.16: Plot of $x\,(n)$

$$x\,(n) = (105 + 5n)\,(u(n)) \tag{5.207}$$

Parameter	Description	Value
$x(0)$	First Term	105
d	Common Difference	5
n	Total terms	179
$x(178)$	Last Term	995
m	No of poles	3

Table 5.11: Given Parameters

On taking Z transform

$$X(z) = \frac{x(0)}{(1-z^{-1})} + \frac{dz^{-1}}{(1-z^{-1})^2} \tag{5.208}$$

$$= \frac{105}{1-z^{-1}} + \frac{5z^{-1}}{(1-z^{-1})^2} \tag{5.209}$$

$$\implies X(z) = \frac{105-100z^{-1}}{(1-z^{-1})^2} \quad |z|>1 \tag{5.210}$$

$$y(n) = x(n) * u(n) \tag{5.211}$$

$$\implies Y(z) = X(z)\,U(z) \tag{5.212}$$

$$= \frac{105-100z^{-1}}{(1-z^{-1})^2}\frac{1}{(1-z^{-1})} \tag{5.213}$$

$$= \frac{105-100z^{-1}}{(1-z^{-1})^3} \quad |z|>1 \tag{5.214}$$

Using contour integration to find the inverse Z-transform:

$$\implies y(178) = \frac{1}{2\pi j}\oint_C Y(z)\ z^{177}\,dz \tag{5.215}$$

$$= \frac{1}{2\pi j}\oint_C \frac{\left(105-100z^{-1}\right)z^{177}}{(1-z^{-1})^3}\,dz \tag{5.216}$$

We can observe that there is only a 3 times repeated pole at $z=1$,

$$\implies R = \frac{1}{(m-1)!}\lim_{z\to a}\frac{d^{m-1}}{dz^{m-1}}\left((z-a)^m f(z)\right) \tag{5.217}$$

$$= \frac{1}{(2)!} \lim_{z \to 1} \frac{d^2}{dz^2} \left((z-1)^3 \frac{\left(105 - 100z^{-1}\right) z^{180}}{(z-1)^3} \right) \tag{5.218}$$

$$= \frac{1}{2} \lim_{z \to 1} \frac{d^2}{dz^2} \left(105z^{180} - 100z^{179}\right) \tag{5.219}$$

$$= 98450 \tag{5.220}$$

$$\therefore y(178) = 98450 \tag{5.221}$$

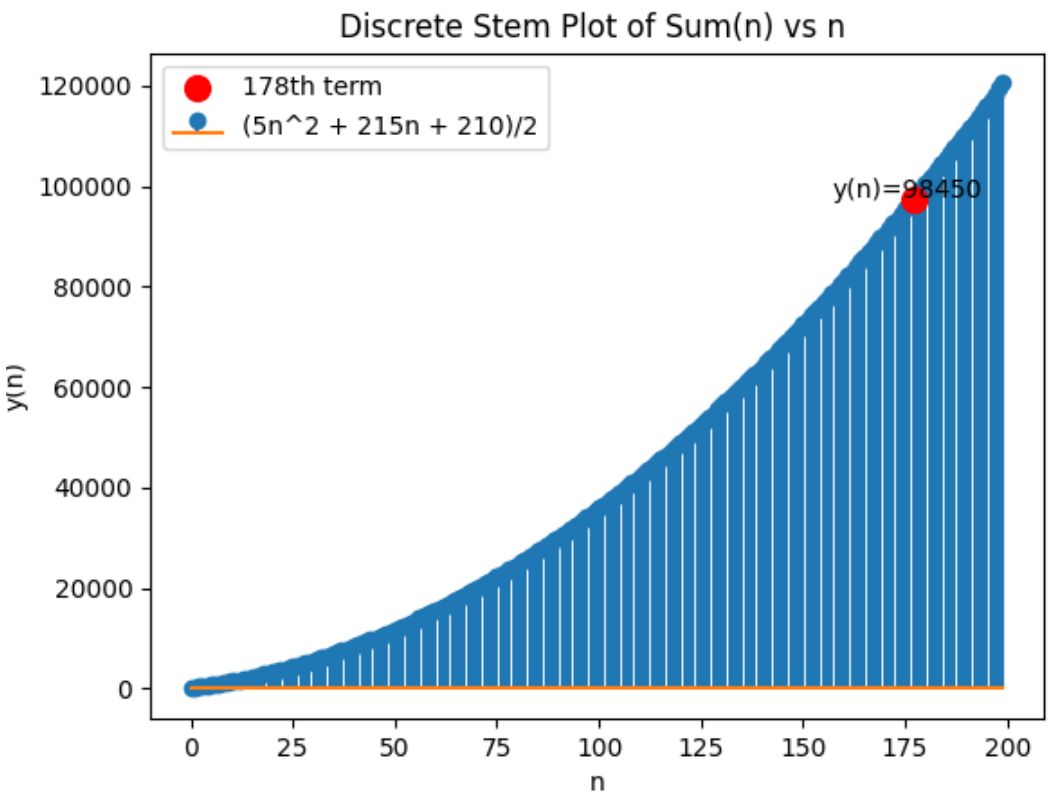

Figure 5.17: Plot of $x(n)$ *vs* n

5.13 Find the sum of odd numbers between 0 and 50.

Solution:

5.14 A ladder has rungs 25cm apart.The rungs decrease uniformly in length from 45cm at the bottom to 25cm at the top.If the top and bottom rungs are 2 and 1/2 meter apart.what is length of wood required for the rungs?

5.15 Q2) The sum of the third and the seventh terms of AP is 6 and their product is 8. Find the sum of first sixteen terms of the AP

Solution:

Chapter 6

Laplace Transform

6.0.1 You are riding in an automobile of mass 3000 kg. Assuming that you are examining the oscillation characteristics of its suspension system. The suspension sags 15 cm when the entire automobile is placed on it. Also, the amplitude of oscillation decreases by 50% during one complete oscillation. Estimate the values of

(a) The spring constant K

(b) The damping constant b for the spring and shock absorber system of one wheel, assuming that each wheel supports 750 kg.

Solution: The parameters are :

Parameter	**Value(SI)**	**Description**
x_0	0.15	Initial spring compression
m	750	Mass
g	9.8	Gravitational acc
k	mg/x_0	Spring constant
b		Damping constant

Table 6.1: Input Parameters

Parameter	Value(SI)	Description
x		Spring Extension
F_1	kx	Spring Force
F_2	$b\frac{dx}{dt}$	Damping Force
s		Complex Frequency
s_1, s_2		Values of s

Table 6.2: Intermediate Parameters

Initially the automobile is in rest, so we can use,

$$mg = kx_0 \tag{6.1}$$

$$\implies k = \frac{mg}{x_0} \tag{6.2}$$

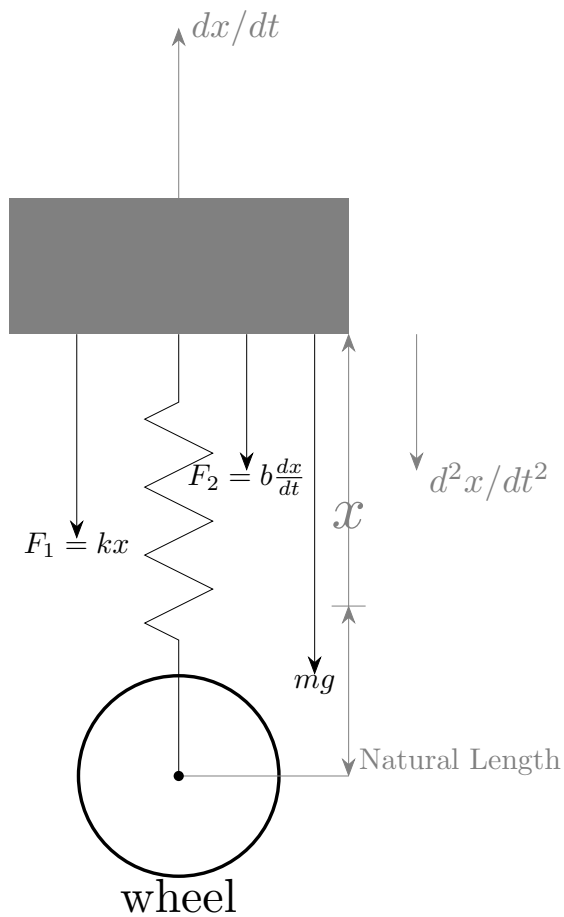

Figure 6.1: FBD of the damped oscillation system

Now, as the oscillation begins, from the FBD, we have net force on the mass as,

$$F = F_1 + F_2 + mgu(t) \tag{6.3}$$

$$\implies -m\frac{d^2x(t)}{dt^2} = kx(t) + b\frac{dx(t)}{dt} + mgu(t) \tag{6.4}$$

$$\implies \frac{d^2x(t)}{dt^2} + \left(\frac{b}{m}\right)\frac{dx(t)}{dt} + \left(\frac{k}{m}\right)x(t) = -gu(t) \tag{6.5}$$

Now, taking the Laplace transform on both sides,

$$s^2X(s) + \frac{b}{m}sX(s) + \frac{k}{m}X(s) = -\frac{g}{s} \tag{6.6}$$

$$\implies X(s) = -\frac{g}{s\left(s^2 + \frac{b}{m}s + \frac{k}{m}\right)} \tag{6.7}$$

$$\implies X(s) = -\frac{g}{s(s-s_1)(s-s_2)} \tag{6.8}$$

Where

$$s_1 = -\frac{b}{2m} + \sqrt{\left(\frac{b}{2m}\right)^2 - \frac{k}{m}} \tag{6.9}$$

$$s_2 = -\frac{b}{2m} - \sqrt{\left(\frac{b}{2m}\right)^2 - \frac{k}{m}} \tag{6.10}$$

From (6.8) we get,

$$\begin{aligned}\implies X(s) &= \frac{g}{(s_1 - s_2)}\left[\frac{1}{s_2(s - s_2)} - \frac{1}{s_1(s - s_1)}\right] \\ &+ \frac{g}{s_1 s_2}\left(\frac{1}{s}\right)\end{aligned} \tag{6.11}$$

Now again taking the inverse Laplace transform we have,

$$x(t) = \frac{g}{s_1 s_2}u(t) + \frac{g}{(s_1 - s_2)}\left[\frac{1}{s_2}e^{s_2 t} - \frac{1}{s_1}e^{s_1 t}\right]u(t) \tag{6.12}$$

$$\begin{aligned}\implies x(t) &= \sqrt{\left(\frac{mg}{k}\right)^2 + \left(\frac{gb}{2mk}\right)^2}\, e^{-bt/2m}u(t) \\ &\sin\left(\sqrt{\frac{k}{m} - \left(\frac{b}{2m}\right)^2}\, t + \tan^{-1}\left(\frac{2mg\sqrt{\frac{k}{m} - \left(\frac{b}{2m}\right)^2}}{gb}\right)\right) \\ &+ \frac{mg}{k}u(t)\end{aligned} \tag{6.13}$$

(Substituting the values of s_1 and s_2 from (6.9) and (6.10))

From (6.13) we have the amplitude after one time period T,

$$\begin{aligned}&\frac{1}{2}\sqrt{\left(\frac{mg}{k}\right)^2 + \left(\frac{gb}{2mk}\right)^2} = \\ &\sqrt{\left(\frac{mg}{k}\right)^2 + \left(\frac{gb}{2mk}\right)^2}\, e^{-bT/2m}\end{aligned} \tag{6.14}$$

$$\implies e^{\pi b/\sqrt{mk}} = 2 \tag{6.15}$$

$$\implies b = \frac{\sqrt{mk}\ln 2}{\pi} \tag{6.16}$$

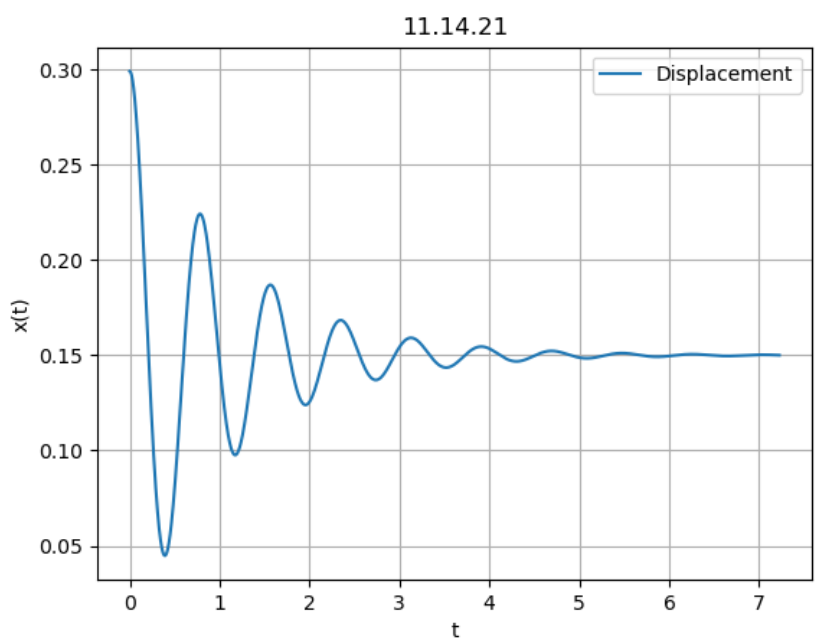

Figure 6.2: Displacement Vs. Time Graph

Chapter 7

Systems

7.0.1 A simple pendulum of length l and having a bob of mass M is suspended in a car. The car is moving in a circular track of radius R with a uniform speed v. If the pendulum makes small oscillations in a radial direction about its equilibrium position, what will be its time period?

7.0.2 A spring balance has a scale that that reads from 0 to 50 kg.The length of the scale is 20 cm.A body is suspended from this balance,when displaced and released, oscillates with a period of 0.6 s.What is weight of the body?

Appendix A

Convolution

A.1 The convolution sum is defined as

$$y(n) = x(n) * h(n) = \sum_{k=-\infty}^{\infty} x\,(k)\,h\,(n-k) \tag{A.1.1}$$

A.2 The unit step function is defined as

$$u(n) = \begin{cases} 1 & n \geq 0 \\ 0 & \text{otherwise} \end{cases} \tag{A.2.1}$$

A.3 If

$$x(n) = 0, \quad n < 0, \tag{A.3.1}$$

from (A.1.1),

$$x(n) * u(n) = \sum_{k=0}^{n} x\,(k) \tag{A.3.2}$$

Appendix B

Z-transform

B.1 The Z-transform of $p(n)$ is defined as

$$P(z) = \sum_{n=-\infty}^{\infty} p(n) z^{-n} \tag{B.1.1}$$

B.2 If

$$p(n) = p_1(n) * p_2(n), \tag{B.2.1}$$

$$P(z) = P_1(z) P_2(z) \tag{B.2.2}$$

B.3

$$nx(n) \overset{\mathcal{Z}}{\longleftrightarrow} -zX'(z) \tag{B.3.1}$$

From (B.3.1)

$$\implies nu\left(n\right) \overset{\mathcal{Z}}{\longleftrightarrow} \frac{z^{-1}}{\left(1-z^{-1}\right)^{2}}, |z|>1 \tag{B.3.2}$$

$$\implies n^{2}u\left(n\right) \overset{\mathcal{Z}}{\longleftrightarrow} \frac{z^{-1}\left(z^{-1}+1\right)}{\left(1-z^{-1}\right)^{3}}, |z|>1 \tag{B.3.3}$$

$$\implies n^{3}u\left(n\right) \overset{\mathcal{Z}}{\longleftrightarrow} \frac{z^{-1}\left(1+4z^{-1}+z^{-2}\right)}{\left(1-z^{-1}\right)^{4}}, |z|>1 \tag{B.3.4}$$

$$\implies n^{4}u\left(n\right) \overset{\mathcal{Z}}{\longleftrightarrow} \frac{z^{-1}\left(1+11z^{-1}+11z^{-2}+z^{-3}\right)}{\left(1-z^{-1}\right)^{5}} \tag{B.3.5}$$

$$\text{where}\,|z|>1$$

B.4

$$x(n-k) \overset{\mathcal{Z}}{\longleftrightarrow} z^{-k}X(z) \tag{B.4.1}$$

Using (B.4.1):

$$nu\left(n-1\right) \overset{\mathcal{Z}}{\longleftrightarrow} z\frac{2z^{-2}}{\left(1-z^{-1}\right)^{2}} \tag{B.4.2}$$

Now ,

$$\frac{(n-1)}{2}u\left(n-2\right) \overset{\mathcal{Z}}{\longleftrightarrow} \frac{z^{-2}}{\left(1-z^{-1}\right)^{2}} \tag{B.4.3}$$

$$\frac{(n-1)\left(n-2\right)}{6}u\left(n-3\right) \overset{\mathcal{Z}}{\longleftrightarrow} \frac{z^{-3}}{\left(1-z^{-1}\right)^{3}} \tag{B.4.4}$$

$$\vdots$$

$$\frac{(n-1)\left(n-2\right)\ldots\left(n-k+1\right)}{(k-1)!}u\left(n-k\right) \overset{\mathcal{Z}}{\longleftrightarrow} \frac{z^{-k}}{\left(1-z^{-1}\right)^{k}} \tag{B.4.5}$$

$$\implies Z^{-1}\left[\frac{z^{-2}}{\left(1-z^{-1}\right)^{2}}\right]=(n-1)\,u\,(n-1) \tag{B.4.6}$$

$$\implies Z^{-1}\left[\frac{z^{-3}}{\left(1-z^{-1}\right)^{3}}\right]=\frac{(n-1)\,(n-2)}{2}u\,(n-1) \tag{B.4.7}$$

$$\implies Z^{-1}\left[\frac{z^{-4}}{\left(1-z^{-1}\right)^{4}}\right]=\frac{(n-1)\,(n-2)\,(n-3)}{6}u\,(n-1) \tag{B.4.8}$$

$$\implies Z^{-1}\left[\frac{z^{-5}}{\left(1-z^{-1}\right)^{5}}\right]=\frac{(n-1)\,(n-2)\,(n-3)\,(n-4)}{24} \tag{B.4.9}$$

$$u\,(n-1)$$

B.5 For a Geometric progression

$$x\,(n)=x\,(0)\,r^{n}u\,(n)\,, \tag{B.5.1}$$

$$\implies X\,(z)=\sum_{n=-\infty}^{\infty}x\,(n)\,z^{-n}=\sum_{n=0}^{\infty}x\,(0)\,r^{n}z^{-n} \tag{B.5.2}$$

$$=\sum_{n=0}^{\infty}x\,(0)\left(rz^{-1}\right)^{n} \tag{B.5.3}$$

$$=\frac{x\,(0)}{1-rz^{-1}},\quad |z|>|r| \tag{B.5.4}$$

B.6 Substituting $r=1$ in (B.5.4),

$$u(n)\overset{\mathcal{Z}}{\longleftrightarrow}U(z)=\frac{1}{1-z^{-1}},\quad |z|>1 \tag{B.6.1}$$

B.7 From (B.3.1) and (B.6.1),

$$nu(n)\overset{\mathcal{Z}}{\longleftrightarrow}\frac{z^{-1}}{(1-z^{-1})^{2}},\quad |z|>1 \tag{B.7.1}$$

B.8 For an AP,

$$x(n) = [x(0) + nd]\, u(n) = x(0)u(n) + dnu(n) \tag{B.8.1}$$

$$\implies X(z) = \frac{x(0)}{1 - z^{-1}} + \frac{dz^{-1}}{(1 - z^{-1})^2}, \quad |z| > 1 \tag{B.8.2}$$

upon substituting from (B.6.1) and (B.7.1).

B.9 From (A.3.2), the sum to n terms of a GP can be expressed as

$$y(n) = x(n) * u(n) \tag{B.9.1}$$

where $x(n)$ is defined in (B.5.1). From (B.2.2), (B.5.4) and (B.6.1),

$$Y(z) = X(z)\, U(z) \tag{B.9.2}$$

$$= \left(\frac{x(0)}{1 - rz^{-1}}\right)\left(\frac{1}{1 - z^{-1}}\right) \quad |z| > |r| \cap |z| > |1| \tag{B.9.3}$$

$$= \frac{x(0)}{(1 - rz^{-1})(1 - z^{-1})} \quad |z| > |r| \tag{B.9.4}$$

which can be expressed as

$$Y(z) = \frac{x(0)}{r - 1}\left(\frac{r}{1 - rz^{-1}} - \frac{1}{1 - z^{-1}}\right) \tag{B.9.5}$$

using partial fractions. Again, from (B.5.4) and (B.6.1), the inverse of the above can be expressed as

$$y(n) = x(0)\left(\frac{r^{n+1} - 1}{r - 1}\right) u(n) \tag{B.9.6}$$

B.10 For the AP $x(n)$, the sum of first $n+1$ terms can be expressed as

$$y(n) = \sum_{k=0}^{n} x(k) \tag{B.10.1}$$

$$\implies y(n) = \sum_{k=-\infty}^{\infty} x(k)u(n-k) \tag{B.10.2}$$

$$= x(n) * u(n) \tag{B.10.3}$$

Taking the Z-transform on both sides, and substituting (B.8.2) and (B.6.1),

$$Y(z) = X(z)U(z) \tag{B.10.4}$$

$$\implies Y(z) = \left(\frac{x(0)}{1-z^{-1}} + \frac{dz^{-1}}{(1-z^{-1})^2}\right)\frac{1}{1-z^{-1}} \quad |z| > 1 \tag{B.10.5}$$

$$= \frac{x(0)}{(1-z^{-1})^2} + \frac{dz^{-1}}{(1-z^{-1})^3}, \quad |z| > 1 \tag{B.10.6}$$

B.11 From (B.4.1) and (B.7.1),

$$(n+1)u(n) \overset{\mathcal{Z}}{\longleftrightarrow} \frac{1}{(1-z^{-1})^2}, \quad |z| > 1, \tag{B.11.1}$$

From (B.11.1) and (B.3.1),

$$n(n+1)u(n) \overset{\mathcal{Z}}{\longleftrightarrow} \frac{z^{-1}}{(1-z^{-1})^3}, \quad |z| > 1, \tag{B.11.2}$$

B.12 Taking the inverse Z-transform of (B.10.6),

$$y(n) = x(0)\left[(n+1)u(n)\right] + \frac{d}{2}\left[n(n+1)u(n)\right] \tag{B.12.1}$$

$$= \frac{n+1}{2}\left\{2x(0) + nd\right\}u(n) \tag{B.12.2}$$

Appendix C

Contour Integration

C.1

$$x(n) \xrightarrow{\text{Z}} X(z) \tag{C.1.1}$$

$$\implies X(z) = \sum_{k=-\infty}^{\infty} x(k) z^{-k} \tag{C.1.2}$$

Multiplying both side with z^{k-1} and integrating on a contour integral enclosing the region of convergence. Where C is a counter-clockwise closed contour in region of convergence.

$$\frac{1}{2\pi j} \oint_C X(z) z^{k-1} dz = \frac{1}{2\pi j} \oint_C \sum_{k=-\infty}^{\infty} x(k) z^{-n+k-1} dz \tag{C.1.3}$$

$$= \sum_{k=-\infty}^{\infty} x(k) \frac{1}{2\pi j} \oint_C z^{-n+k-1}.dz \tag{C.1.4}$$

From cauchy's integral theorem

$$\frac{1}{2\pi j} \oint_C z^{-k} dz = \begin{cases} 1, & k = 1 \\ 0, & k \neq 1 \end{cases} \tag{C.1.5}$$

$$= \delta(1-k) \tag{C.1.6}$$

So eq (C.1.4) becomes

$$\frac{1}{2\pi j}\oint_C X(z)\, z^{k-1} dz = \sum_{k=-\infty}^{\infty} x(k)\,\delta(k-n) \tag{C.1.7}$$

$$\implies x(n) = \frac{1}{2\pi j}\oint_C X(z)\, z^{n-1} dz \tag{C.1.8}$$

Contour integrals like (C.1.8) can be evaluated using Cauchy's residue theorem.

$$x(n) = \frac{1}{2\pi j}\oint_C X(z)\, z^{n-1} dz \tag{C.1.9}$$

$$= \sum \left[\text{Residue of } X(z)\, z^{n-1} \text{ at poles inside } C\right] \tag{C.1.10}$$

C.2 Question: Find the sum of n terms of an AP where common difference $= d$ using Contour Integration.

Solution:

By performing inverse Z transform on S(z) using contour integration

$$s(n) = \frac{1}{2\pi j}\oint_C S(z)\; z^{n-1}\; dz \tag{C.2.1}$$

$$s(n) = \frac{1}{2\pi j}\oint_C \left(\frac{x(0)\, z^{n-1}}{(1-z^{-1})^2} + \frac{dz^{n-2}}{(1-z^{-1})^3}\right)\; dz \tag{C.2.2}$$

For R_1 we can observe that the pole has been repeated twice.

$$R = \frac{1}{(m-1)!}\lim_{z\to a}\frac{d^{m-1}}{dz^{m-1}}\left((z-a)^m f(z)\right) \tag{C.2.3}$$

$$R_1 = \frac{1}{(1)!}\lim_{z\to 1}\frac{d}{dz}\left((z-1)^2\frac{x(0)\, z^{n+1}}{(z-1)^2}\right) \tag{C.2.4}$$

$$= x(0)\,(n+1)\lim_{z\to 1}(z^n) \tag{C.2.5}$$

$$= x(0)\,(n+1) \tag{C.2.6}$$

For R_2 we can observe that the pole has been repeated thrice.

$$R_2 = \frac{1}{(2)!} \lim_{z \to 1} \frac{d^2}{dz^2} \left((z-1)^3 \frac{dz^{n+1}}{(z-1)^3} \right) \tag{C.2.7}$$

$$= \frac{d\,(n+1)}{2} \lim_{z \to 1} \frac{d}{dz} \left(z^n \right) \tag{C.2.8}$$

$$= \frac{d\,(n+1)\,(n)}{2} \lim_{z \to 1} \left(z^{n-1} \right) \tag{C.2.9}$$

$$= \frac{d\,(n)\,(n+1)}{2} \tag{C.2.10}$$

$$\implies R = R_1 + R_2 \tag{C.2.11}$$

Using (C.2.6) and (C.2.10) in (C.2.11)

$$R = x\,(0)\,(n+1) + \frac{d\,(n)\,(n+1)}{2} \tag{C.2.12}$$

Finally,

$$s\,(n) = x\,(0)\,(n+1)\,u\,(n) + d\left(\frac{n\,(n+1)}{2} \right) u\,(n) \tag{C.2.13}$$

$$= \frac{n+1}{2} \left(2x\,(0) + nd \right) u\,(n) \tag{C.2.14}$$

C.3 Question: Find the sum of n terms of GP where common ratio is r using Contour Integration.

Solution:

Symbol	Value	Description
$x(n)$	$x(0)r^n u(n)$	n^{th} n^{th} term of gp G.P
$x(0)$	$x(0)$	1st term of the G.P
d	r	Common ratio
$s(n)$	$\sum_{k=0}^{n} x(k)$	Sum of n terms of GP

$$X(z) = \sum_{n=-\infty}^{\infty} x(n) z^{-n} \tag{C.3.1}$$

$$= \sum_{n=-\infty}^{\infty} x(0) r^n u(n) z^{-n} \tag{C.3.2}$$

$$= \sum_{n=0}^{\infty} x(0) r^n z^{-n} \tag{C.3.3}$$

$$= \frac{x(0)}{1 - rz^{-1}} \tag{C.3.4}$$

$$U(z) = \frac{1}{1 - z^{-1}} \quad |z| > 1 \tag{C.3.5}$$

Now we will perform inverse Z transform on S(z) using contour integration to find s(n)

$$s(n) = \frac{1}{2\pi j} \oint_C S(z)\, z^{n-1}\, dz \tag{C.3.10}$$

$$= \frac{1}{2\pi j} \oint_C \frac{x(0) z^{n-1}}{(1 - r z^{-1})(1 - z^{-1})}\, dz \tag{C.3.11}$$

$$= \frac{1}{2\pi j} \oint_C \frac{x(0) z^{n+1}}{(z - r)(z - 1)}\, dz \tag{C.3.12}$$

$$= \frac{x(0)}{r - 1} \left(\frac{1}{2\pi j} \oint_C \frac{z^{n+1}}{z - r}\, dz - \frac{1}{2\pi j} \oint_C \frac{z^{n+1}}{z - 1} \right)\, dz \tag{C.3.13}$$

we already know;

$$R = \frac{1}{(m-1)!} \lim_{z \to a} \frac{d^{m-1}}{dz^{m-1}} \left((z - a)^m f(z) \right) \tag{C.3.14}$$

Now for first contour integral,

$$R_1 = \frac{1}{(1-1)!} \lim_{z \to a} \left((z - a) f(z) \right) \tag{C.3.15}$$

$$= \lim_{z \to r} \left((z - r) \frac{z^{n+1}}{z - r} \right) \tag{C.3.16}$$

$$= \lim_{z \to r} \left(z^{n+1} \right) \tag{C.3.17}$$

$$= r^{n+1} \tag{C.3.18}$$

for second contour integral,

$$R_2 = \frac{1}{(1-1)!} \lim_{z \to a} \left((z-a) f(z) \right) \tag{C.3.19}$$

$$= \lim_{z \to 1} \left((z-1) \frac{z^{n+1}}{z-1} \right) \tag{C.3.20}$$

$$= \lim_{z \to 1} \left(z^{n+1} \right) \tag{C.3.21}$$

$$= 1 \tag{C.3.22}$$

So finally the sum of n terms of the GP is given by:

$$s(n) = \frac{x(0)}{r-1} \left(R_1 - R_2 \right) \tag{C.3.23}$$

$$= \frac{x(0)}{r-1} \left(r^{n+1} - 1 \right) \tag{C.3.24}$$