# NTA JEE Mains Jan 2026

| | |
|---|---|
| Application No | 260310300254 |
| Candidate Name | SHIBAM CHAKRABORTY |
| Roll No. | JH010100296 |
| Test Date | 22/01/2026 |
| Test Time | 9:00 AM - 12:00 PM |
| Subject | B. Tech |

Section : **Mathematics Section A**

**Q.1** Let the solution curve of the differential equation $xdy - ydx = \sqrt{x^2 + y^2}\,dx$, $x > 0$, $y(1) = 0$, be $y = y(x)$. Then $y(3)$ is equal to

**Options**
1. 6
2. 4
3. 1
4. 2

Question Type : **MCQ**
Question ID : **444792169**
Option 1 ID : **444792586**
Option 2 ID : **444792585**
Option 3 ID : **444792583**
Option 4 ID : **444792584**
Status : **Answered**
Chosen Option : **4**

**Q.2** If the line $\alpha x + 2y = 1$, where $\alpha \in \mathbb{R}$, does not meet the hyperbola $x^2 - 9y^2 = 9$, then a possible value of $\alpha$ is:

**Options**
1. 0.5
2. 0.8
3. 0.6
4. 0.7

Question Type : **MCQ**
Question ID : **444792159**
Option 1 ID : **444792543**
Option 2 ID : **444792546**
Option 3 ID : **444792544**
Option 4 ID : **444792545**
Status : **Answered**
Chosen Option : **1**

**Q.3** If the chord joining the points $P_1(x_1, y_1)$ and $P_2(x_2, y_2)$ on the parabola $y^2 = 12x$ subtends a right angle at the vertex of the parabola, then $x_1x_2 - y_1y_2$ is equal to

**Options**
1. 288
2. 284
3. 292
4. 280

Question Type : **MCQ**
Question ID : **444792160**
Option 1 ID : **444792549**
Option 2 ID : **444792548**
Option 3 ID : **444792550**
Option 4 ID : **444792547**
Status : **Not Answered**
Chosen Option : **--**

**Q.4** Two distinct numbers $a$ and $b$ are selected at random from 1, 2, 3,..., 50. The probability, that their product $ab$ is divisible by 3, is

**Options**
1. $\frac{272}{1225}$
2. $\frac{664}{1225}$
3. $\frac{8}{25}$
4. $\frac{561}{1225}$

Question Type : **MCQ**
Question ID : **444792157**
Option 1 ID : **444792536**
Option 2 ID : **444792535**
Option 3 ID : **444792538**
Option 4 ID : **444792537**
Status : **Answered**
Chosen Option : **4**

**Q.5** Let the set of all values of $r$, for which the circles $(x+1)^2+(y+4)^2=r^2$ and $x^2+y^2-4x-2y-4=0$ intersect at two distinct points be the interval $(\alpha, \beta)$. Then $\alpha\beta$ is equal to

**Options**
1. 24
2. 25
3. 20
4. 21

Question Type : **MCQ**
Question ID : **444792161**
Option 1 ID : **444792552**
Option 2 ID : **444792551**
Option 3 ID : **444792554**
Option 4 ID : **444792553**
Status : **Not Answered**
Chosen Option : **--**

**Q.6** If the image of the point P(1, 2, $a$) in the line $\frac{x-6}{3}=\frac{y-7}{2}=\frac{7-z}{2}$ is Q(5, $b$, c), then $a^2+b^2+c^2$ is equal to

**Options**
1. 293
2. 264
3. 298
4. 283

Question Type : **MCQ**
Question ID : **444792165**
Option 1 ID : **444792569**
Option 2 ID : **444792567**
Option 3 ID : **444792570**
Option 4 ID : **444792568**
Status : **Not Answered**
Chosen Option : **--**

**Q.7** If a random variable $x$ has the probability distribution

| $x$ | 0 | 1 | 2 | 3 | 4 | 5 | 6 | 7 |
|---|---|---|---|---|---|---|---|---|
| $P(x)$ | 0 | 2k | k | 3k | $2k^2$ | 2k | $k^2 + k$ | $7k^2$ |

then $P(3 < x \leq 6)$ is equal to

**Options**
1. 0.33
2. 0.64
3. 0.22
4. 0.34

Question Type : **MCQ**
Question ID : **444792158**
Option 1 ID : **444792542**
Option 2 ID : **444792540**
Option 3 ID : **444792541**
Option 4 ID : **444792539**
Status : **Answered**
Chosen Option : **4**

**Q.8** The value of $\int_{-\frac{\pi}{2}}^{\frac{\pi}{2}} \left(\frac{1}{[x]+4}\right) dx$, where [•] denotes the greatest integer function, is

**Options**
1. $\frac{1}{60}(\pi - 7)$
2. $\frac{1}{60}(21\pi - 1)$
3. $\frac{7}{60}(\pi - 3)$
4. $\frac{7}{60}(3\pi - 1)$

Question Type : **MCQ**
Question ID : **444792170**
Option 1 ID : **444792589**
Option 2 ID : **444792590**
Option 3 ID : **444792588**
Option 4 ID : **444792587**
Status : **Answered**
Chosen Option : **4**

**Q.9** The coefficient of $x^{48}$ in $(1+x)+2(1+x)^2+3(1+x)^3+\ldots+100(1+x)^{100}$ is equal to

**Options**
1. $100 \cdot {}^{101}C_{49} - {}^{101}C_{50}$
2. ${}^{100}C_{50} + {}^{101}C_{49}$
3. $100 \cdot {}^{100}C_{49} - {}^{100}C_{50}$
4. $100 \cdot {}^{100}C_{49} - {}^{100}C_{48}$

Question Type : **MCQ**
Question ID : **444792156**
Option 1 ID : **444792533**
Option 2 ID : **444792532**
Option 3 ID : **444792531**
Option 4 ID : **444792534**
Status : **Answered**
Chosen Option : **3**

**Q.10** Let the relation R on the set $M = \{1, 2, 3, \ldots, 16\}$ be given by $R = \{(x, y) : 4y = 5x - 3, x, y \in M\}$.

Then the minimum number of elements required to be added in R, in order to make the relation symmetric, is equal to

**Options**
1. 2
2. 1
3. 4
4. 3

Question Type : **MCQ**
Question ID : **444792151**
Option 1 ID : **444792511**
Option 2 ID : **444792514**
Option 3 ID : **444792513**
Option 4 ID : **444792512**
Status : **Answered**
Chosen Option : **3**

**Q.11** Let $f:[1,\infty)\to\mathbb{R}$ be a differentiable function. If $6\int_1^x f(t)dt = 3x f(x) + x^3 - 4$ for all $x \geq 1$, then the value of $f(2) - f(3)$ is

**Options**
1. $-3$
2. $4$
3. $-4$
4. $3$

Question Type : **MCQ**
Question ID : **444792167**
Option 1 ID : **444792577**
Option 2 ID : **444792575**
Option 3 ID : **444792578**
Option 4 ID : **444792576**
Status : **Answered**
Chosen Option : **3**

**Q.12** The number of distinct real solutions of the equation $x|x+4| + 3|x+2| + 10 = 0$ is

**Options**
1. $0$
2. $1$
3. $3$
4. $2$

Question Type : **MCQ**
Question ID : **444792153**
Option 1 ID : **444792519**
Option 2 ID : **444792520**
Option 3 ID : **444792522**
Option 4 ID : **444792521**
Status : **Answered**
Chosen Option : **1**

**Q.13** Let $\overrightarrow{AB}=2\hat{i}+4\hat{j}-5\hat{k}$ and $\overrightarrow{AD}=\hat{i}+2\hat{j}+\lambda\hat{k}, \lambda \in \mathbb{R}$. Let the projection of the vector $\vec{v}=\hat{i}+\hat{j}+\hat{k}$ on the diagonal $\overrightarrow{AC}$ of the parallelogram ABCD be of length one unit. If α, β, where α > β, be the roots of the equation $\lambda^2x^2 - 6\lambda x + 5 = 0$, then $2\alpha - \beta$ is equal to

**Options**
1. 3
2. 1
3. 6
4. 4

Question Type : **MCQ**
Question ID : **444792163**
Option 1 ID : **444792560**
Option 2 ID : **444792559**
Option 3 ID : **444792562**
Option 4 ID : **444792561**
Status : **Not Answered**
Chosen Option : **--**

**Q.14** If the sum of the first four terms of an A.P. is 6 and the sum of its first six terms is 4, then the sum of its first twelve terms is

**Options**
1. –20
2. –26
3. –22
4. –24

Question Type : **MCQ**
Question ID : **444792155**
Option 1 ID : **444792527**
Option 2 ID : **444792530**
Option 3 ID : **444792528**
Option 4 ID : **444792529**
Status : **Answered**
Chosen Option : **3**

**Q.15** The number of solutions of $\tan^{-1}4x+\tan^{-1}6x=\frac{\pi}{6}$, where $-\frac{1}{2\sqrt{6}}<x<\frac{1}{2\sqrt{6}}$, is equal to

**Options**
1. 1
2. 0
3. 3
4. 2

Question Type : **MCQ**
Question ID : **444792162**
Option 1 ID : **444792556**
Option 2 ID : **444792555**
Option 3 ID : **444792558**
Option 4 ID : **444792557**
Status : **Answered**
Chosen Option : **2**

**Q.16** Let the line $x=-1$ divide the area of the region $\{(x, y) : 1+x^2 \le y \le 3-x\}$ in the ratio $m : n$, gcd $(m, n) = 1$. Then $m+n$ is equal to

**Options**
1. 28
2. 27
3. 26
4. 25

Question Type : **MCQ**
Question ID : **444792168**
Option 1 ID : **444792582**
Option 2 ID : **444792581**
Option 3 ID : **444792580**
Option 4 ID : **444792579**
Status : **Not Answered**
Chosen Option : **--**

**Q.17** Let $f(x)=x^{2025}-x^{2000}$, $x \in [0, 1]$ and the minimum value of the function $f(x)$ in the interval $[0, 1]$ be $(80)^{80}(n)^{-81}$. Then $n$ is equal to

**Options**
1. $-40$
2. $-41$
3. $-81$
4. $-80$

Question Type : **MCQ**
Question ID : **444792166**
Option 1 ID : **444792573**
Option 2 ID : **444792574**
Option 3 ID : **444792572**
Option 4 ID : **444792571**
Status : **Answered**
Chosen Option : **1**

**Q.18** Let P(α, β, γ) be the point on the line $\frac{x-1}{2}=\frac{y+1}{-3}=z$ at a distance $4\sqrt{14}$ from the point (1, –1, 0) and nearer to the origin. Then the shortest distance, between the lines $\frac{x-\alpha}{1}=\frac{y-\beta}{2}=\frac{z-\gamma}{3}$ and $\frac{x+5}{2}=\frac{y-10}{1}=\frac{z-3}{1}$, is equal to

**Options**

1. $2\sqrt{\frac{7}{4}}$
2. $4\sqrt{\frac{5}{7}}$
3. $4\sqrt{\frac{7}{5}}$
4. $7\sqrt{\frac{5}{4}}$

Question Type : **MCQ**
Question ID : **444792164**
Option 1 ID : **444792564**
Option 2 ID : **444792563**
Option 3 ID : **444792566**
Option 4 ID : **444792565**
Status : **Answered**
Chosen Option : **3**

**Q.19** If the domain of the function $f(x)=\sin^{-1}\left(\frac{5-x}{3+2x}\right)+\frac{1}{\log_e(10-x)}$ is $(-\infty, \alpha] \cup [\beta, \gamma) - \{\delta\}$, then $6(\alpha+\beta+\gamma+\delta)$ is equal to

**Options**

1. 70
2. 66
3. 68
4. 67

Question Type : **MCQ**
Question ID : **444792152**
Option 1 ID : **444792518**
Option 2 ID : **444792515**
Option 3 ID : **444792517**
Option 4 ID : **444792516**
Status : **Not Answered**
Chosen Option : **--**

**Q.20** If $A=\begin{bmatrix}2 & 3\\ 3 & 5\end{bmatrix}$, then the determinant of the matrix $(A^{2025}-3A^{2024}+A^{2023})$ is

**Options**
1. 28
2. 24
3. 12
4. 16

Question Type : **MCQ**
Question ID : **444792154**
Option 1 ID : **444792526**
Option 2 ID : **444792525**
Option 3 ID : **444792523**
Option 4 ID : **444792524**
Status : **Answered**
Chosen Option : **2**

Section : **Mathematics Section B**

**Q.21** Let A be a $3\times 3$ matrix such that $A+A^T=O$. If $A\begin{bmatrix}1\\-1\\0\end{bmatrix}=\begin{bmatrix}3\\3\\2\end{bmatrix}$, $A^2\begin{bmatrix}1\\-1\\0\end{bmatrix}=\begin{bmatrix}-3\\19\\-24\end{bmatrix}$

and $det(adj(2\ adj\ (A+I)))=(2)^{\alpha}\cdot(3)^{\beta}\cdot(11)^{\gamma}$, $\alpha, \beta, \gamma$ are non-negative integers,

then $\alpha+\beta+\gamma$ is equal to _____

Given Answer : --

Question Type : **SA**
Question ID : **444792172**
Status : **Not Answered**

**Q.22** Let $\alpha=\frac{-1+i\sqrt{3}}{2}$ and $\beta=\frac{-1-i\sqrt{3}}{2}$, $i=\sqrt{-1}$. If

$(7-7\alpha+9\beta)^{20}+(9+7\alpha-7\beta)^{20}+(-7+9\alpha+7\beta)^{20}+(14+7\alpha+7\beta)^{20}=m^{10}$,

then $m$ is _____

Given Answer : --

Question Type : **SA**
Question ID : **444792171**
Status : **Not Answered**

**Q.23** Let ABC be a triangle. Consider four points $p_1, p_2, p_3, p_4$ on the side AB, five points $p_5, p_6, p_7, p_8, p_9$ on the side BC, and four points $p_{10}, p_{11}, p_{12}, p_{13}$ on the side AC. None of these points is a vertex of the triangle ABC. Then the total number of pentagons, that can be formed by taking all the vertices from the points $p_1, p_2, \cdots, p_{13}$, is _____

Given Answer : **1284**

Question Type : **SA**
Question ID : **444792173**
Status : **Answered**

**Q.24** If $\frac{\cos^2 48° - \sin^2 12°}{\sin^2 24° - \sin^2 6°} = \frac{\alpha + \beta\sqrt{5}}{2}$, where $\alpha, \beta \in \mathbb{N}$, then $\alpha + \beta$ is equal to _____

Given Answer : --

Question Type : **SA**
Question ID : **444792174**
Status : **Not Answered**

**Q.25** If $\int (\sin x)^{\frac{-11}{2}} (\cos x)^{\frac{-5}{2}} dx =$

$-\frac{p_1}{q_1}(\cot x)^{\frac{9}{2}} - \frac{p_2}{q_2}(\cot x)^{\frac{5}{2}} - \frac{p_3}{q_3}(\cot x)^{\frac{1}{2}} + \frac{p_4}{q_4}(\cot x)^{\frac{-3}{2}} + C$, where $p_i$ and $q_i$ are positive integers with $gcd(p_i, q_i) = 1$ for $i = 1, 2, 3, 4$ and C is the constant of integration, then $\frac{15 p_1 p_2 p_3 p_4}{q_1 q_2 q_3 q_4}$ is equal to _____

Given Answer : --

Question Type : **SA**
Question ID : **444792175**
Status : **Not Answered**

Section : **Physics Section A**

**Q.26** Electric field in a region is given by $\vec{E} = Ax\hat{i} + By\hat{j}$ , where $A = 10$ V/m$^2$ and $B = 5$ V/m$^2$. If the electric potential at a point (10, 20) is 500 V, then the electric potential at origin is_____V.

**Options**
1. 2000
2. 1000
3. 500
4. 0

Question Type : **MCQ**
Question ID : **444792189**
Option 1 ID : **444792651**
Option 2 ID : **444792650**
Option 3 ID : **444792649**
Option 4 ID : **444792648**
Status : **Answered**
Chosen Option : **3**

**Q.27**

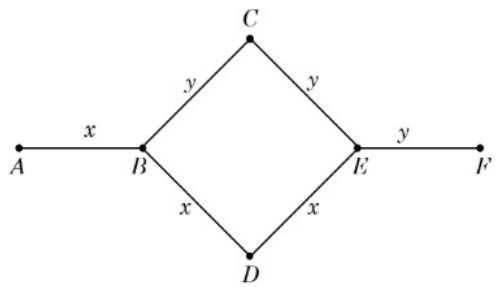

Rods $x$ and $y$ of equal dimensions but of different materials are joined as shown in figure. Temperatures of end points $A$ and $F$ are maintained at 100 °C and 40 °C respectively. Given the thermal conductivity of rod $x$ is three times of that of rod $y$, the temperature at junction points $B$ and $E$ are (close to):

**Options**
1. 80 °C and 60 °C respectively
2. 60 °C and 45 °C respectively
3. 80 °C and 70 °C respectively
4. 89 °C and 73 °C respectively

Question Type : **MCQ**
Question ID : **444792182**
Option 1 ID : **444792620**
Option 2 ID : **444792621**
Option 3 ID : **444792623**
Option 4 ID : **444792622**
Status : **Answered**
Chosen Option : **1**

**Q.28** Match the **LIST-I** with **LIST-II**

| | List-I | | List-II |
|---|---|---|---|
| A. | Spring constant | I. | $M L^2 T^{-2} K^{-1}$ |
| B. | Thermal conductivity | II. | $M L^0 T^{-2}$ |
| C. | Boltzmann constant | III. | $M L^2 T^{-3} A^{-2}$ |
| D. | Inductive reactance | IV. | $M L T^{-3} K^{-1}$ |

Choose the ***correct*** answer from the options given below:

**Options**
1. A-III, B-II, C-IV, D-I
2. A-I, B-IV, C-II, D-III
3. A-II, B-I, C-IV, D-III
4. A-II, B-IV, C-I, D-III

Question Type : **MCQ**
Question ID : **444792176**
Option 1 ID : **444792597**
Option 2 ID : **444792596**
Option 3 ID : **444792599**
Option 4 ID : **444792598**
Status : **Answered**
Chosen Option : **4**

**Q.29** 7.9 MeV α-particle scatters from a target material of atomic number 79. From the given data the estimated diameter of nuclei of the target material is (approximately) _____m.

$$\left[\frac{1}{4\pi \epsilon_o} = 9\times10^9 \text{ Nm}^2/\text{C}^2 \text{ and electron charge} = 1.6\times10^{-19}\text{ C}\right]$$

**Options**
1. $5.76 \times 10^{-14}$
2. $1.69 \times 10^{-12}$
3. $2.88 \times 10^{-14}$
4. $1.44 \times 10^{-13}$

Question Type : **MCQ**
Question ID : **444792193**
Option 1 ID : **444792667**
Option 2 ID : **444792664**
Option 3 ID : **444792665**
Option 4 ID : **444792666**
Status : **Not Answered**
Chosen Option : **--**

Q.30 Given below are two statements:

**Statement I:** Pressure of a fluid is exerted only on a solid surface in contact as the fluid-pressure does not exist everywhere in a still fluid.

**Statement II:** Excess potential energy of the molecules on the surface of a liquid, when compared to interior, results in surface tension.

In the light of the above statements, choose the ***correct*** answer from the options given below

Options
1. Both Statement I and Statement II are true
2. Statement I is true but Statement II is false
3. Both Statement I and Statement II are false
4. Statement I is false but Statement II is true

Question Type : **MCQ**
Question ID : **444792183**
Option 1 ID : **444792624**
Option 2 ID : **444792626**
Option 3 ID : **444792625**
Option 4 ID : **444792627**
Status : **Answered**
Chosen Option : **4**

Q.31

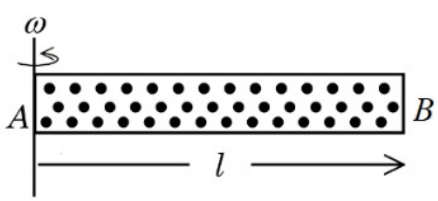

A cylindrical tube $AB$ of length $l$, closed at both ends contains an ideal gas of 1 mol having molecular weight $M$. The tube is rotated in a horizontal plane with constant angular velocity $\omega$ about an axis perpendicular to $AB$ and passing through the edge at end $A$, as shown in the figure. If $P_A$ and $P_B$ are the pressures at $A$ and $B$ respectively, then
(Consider the temperature is same at all points in the tube)

Options
1. $P_B = P_A \exp(M\omega^2 l^2/3RT)$
2. $P_B = P_A \exp(M\omega^2 l^2/RT)$
3. $P_B = P_A$
4. $P_B = P_A \exp(M\omega^2 l^2/2RT)$

Question Type : **MCQ**
Question ID : **444792184**
Option 1 ID : **444792630**
Option 2 ID : **444792631**
Option 3 ID : **444792628**
Option 4 ID : **444792629**
Status : **Answered**
Chosen Option : **3**

**Q.32** The volume of an ideal gas increases 8 times and temperature becomes $(1/4)^{th}$ of initial temperature during a reversible change. If there is no exchange of heat in this process ($\Delta Q = 0$) then identify the gas from the following options (Assuming the gases given in the options are ideal gases):

**Options**
1. $CO_2$
2. He
3. $O_2$
4. $NH_3$

Question Type : **MCQ**
Question ID : **444792185**
Option 1 ID : **444792635**
Option 2 ID : **444792634**
Option 3 ID : **444792633**
Option 4 ID : **444792632**
Status : **Answered**
Chosen Option : **2**

**Q.33**

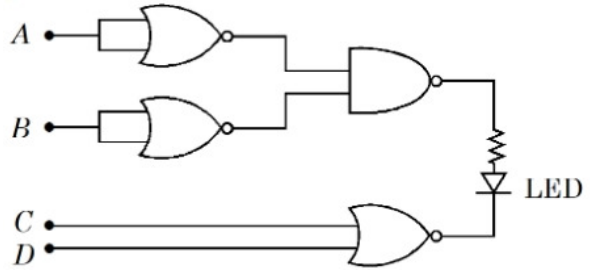

Find the correct combination of A, B, C and D inputs which can cause the LED to glow.

**Options**
1. 0100
2. 1101
3. 1000
4. 0011

Question Type : **MCQ**
Question ID : **444792195**
Option 1 ID : **444792674**
Option 2 ID : **444792673**
Option 3 ID : **444792675**
Option 4 ID : **444792672**
Status : **Answered**
Chosen Option : **3**

**Q.34** A projectile is thrown upward at an angle 60° with the horizontal. The speed of the projectile is 20 m/s when its direction of motion is 45° with the horizontal. The initial speed of the projectile is _____ m/s.

**Options**
1. $40$
2. $20\sqrt{2}$
3. $20\sqrt{3}$
4. $40\sqrt{2}$

Question Type : **MCQ**
Question ID : **444792179**
Option 1 ID : **444792608**
Option 2 ID : **444792610**
Option 3 ID : **444792611**
Option 4 ID : **444792609**
Status : **Answered**
Chosen Option : **3**

**Q.35** The minimum frequency of photon required to break a particle of mass 15.348 amu into 4 α particles is _____ kHz.
[mass of He nucleus = 4.002 amu, 1 amu = $1.66 \times 10^{-27}$ kg, h = $6.6 \times 10^{-34}$ J.s and c = $3 \times 10^{8}$ m/s]

**Options**
1. $9 \times 10^{19}$
2. $14.94 \times 10^{19}$
3. $14.94 \times 10^{20}$
4. $9 \times 10^{20}$

Question Type : **MCQ**
Question ID : **444792194**
Option 1 ID : **444792671**
Option 2 ID : **444792669**
Option 3 ID : **444792670**
Option 4 ID : **444792668**
Status : **Not Answered**
Chosen Option : **--**

**Q.36**

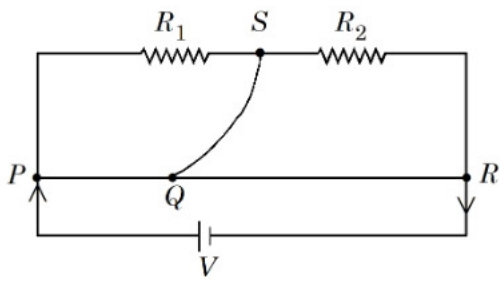

A meter bridge with two resistances $R_1$ and $R_2$ as shown in figure was balanced (null point) at 40 cm from the point $P$. The null point changed to 50 cm from the point $P$, when 16 Ω resistance is connected in parallel to $R_2$. The values of resistances $R_1$ and $R_2$ are _____.

**Options**

1. $R_2 = 8\ \Omega,\ R_1 = \frac{16}{3}\ \Omega$
2. $R_2 = 12\ \Omega,\ R_1 = \frac{12}{3}\ \Omega$
3. $R_2 = 4\ \Omega,\ R_1 = \frac{4}{3}\ \Omega$
4. $R_2 = 16\ \Omega,\ R_1 = \frac{16}{3}\ \Omega$

Question Type : **MCQ**
Question ID : **444792177**
Option 1 ID : **444792601**
Option 2 ID : **444792602**
Option 3 ID : **444792600**
Option 4 ID : **444792603**
Status : **Answered**
Chosen Option : **1**

**Q.37** A simple pendulum has a bob with mass $m$ and charge $q$. The pendulum string has negligible mass. When a uniform and horizontal electric field $\vec{E}$ is applied, the tension in the string changes. The final tension in the string, when pendulum attains an equilibrium position is _____.
(g: acceleration due to gravity)

**Options**
1. $\sqrt{m^2g^2+q^2E^2}$
2. $mg+qE$
3. $mg-qE$
4. $\sqrt{m^2g^2-q^2E^2}$

Question Type : **MCQ**
Question ID : **444792188**
Option 1 ID : **444792645**
Option 2 ID : **444792644**
Option 3 ID : **444792646**
Option 4 ID : **444792647**
Status : **Not Answered**
Chosen Option : **--**

**Q.38** A solid sphere of mass 5 kg and radius 10 cm is kept in contact with another solid sphere of mass 10 kg and radius 20 cm. The moment of inertia of this pair of spheres about the tangent passing through the point of contact is _____ kg.m$^2$.

**Options**
1. 0.72
2. 0.63
3. 0.36
4. 0.18

Question Type : **MCQ**
Question ID : **444792181**
Option 1 ID : **444792619**
Option 2 ID : **444792616**
Option 3 ID : **444792618**
Option 4 ID : **444792617**
Status : **Not Answered**
Chosen Option : **--**

**Q.39** The escape velocity from a spherical planet $A$ is 10 km/s. The escape velocity from another planet $B$ whose density and radius are 10% of those of planet $A$, is _____ m/s.

**Options**

1. $200\sqrt{5}$
2. $100\sqrt{10}$
3. $1000\sqrt{2}$
4. $1000$

Question Type : **MCQ**
Question ID : **444792178**
Option 1 ID : **444792607**
Option 2 ID : **444792606**
Option 3 ID : **444792605**
Option 4 ID : **444792604**
Status : **Answered**
Chosen Option : **2**

**Q.40**

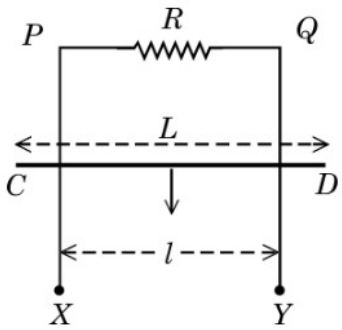

$XPQY$ is a vertical smooth long loop having a total resistance $R$ where $PX$ is parallel to $QY$ and separation between them is $l$. A constant magnetic field $B$ perpendicular to the plane of the loop exists in the entire space. A rod $CD$ of length $L (L > l)$ and mass $m$ is made to slide down from rest under the gravity as shown in figure. The terminal speed acquired by the rod is _____ m/s. (g = acceleration due to gravity)

**Options**

1. $\frac{mgR}{B^2l^2}$
2. $\frac{2mgR}{B^2l^2}$
3. $\frac{2mgR}{B^2L^2}$
4. $\frac{8mgR}{B^2l^2}$

Question Type : **MCQ**
Question ID : **444792186**
Option 1 ID : **444792636**
Option 2 ID : **444792637**
Option 3 ID : **444792638**
Option 4 ID : **444792639**
Status : **Answered**
Chosen Option : **3**

**Q.41**

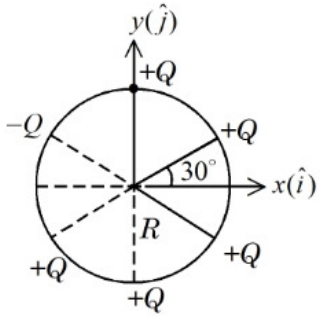

Six point charges are kept 60° apart from each other on the circumference of a circle of radius $R$ as shown in figure. The net electric field at the center of the circle is _____.

($\in_o$ is permittivity of free space)

**Options**

1. $-\left(\dfrac{5Q}{8\pi \in_o R^2}\right)\left(\hat{i} - 3\hat{j}\right)$
2. $-\dfrac{5Q}{8\pi \in_o R^2}\left(\hat{i} + \sqrt{3}\hat{j}\right)$
3. $\dfrac{Q}{4\pi \in_o R^2}\left(\sqrt{3}\,\hat{i} - \hat{j}\right)$
4. $-\dfrac{Q}{4\pi \in_o R^2}\left(\sqrt{3}\,\hat{i} - \hat{j}\right)$

Question Type : **MCQ**
Question ID : **444792187**
Option 1 ID : **444792641**
Option 2 ID : **444792640**
Option 3 ID : **444792643**
Option 4 ID : **444792642**
Status : **Answered**
Chosen Option : **2**

**Q.42** Three identical coils $C_1$, $C_2$ and $C_3$ are closely placed such that they share a common axis. $C_2$ is exactly midway. $C_1$ carries current $I$ in anti-clockwise direction while $C_3$ carries current $I$ in clockwise direction. An induced current flows through $C_2$ will be in clockwise direction when

**Options**
1. $C_1$ and $C_3$ move with equal speeds away from $C_2$
2. $C_1$ moves towards $C_2$ and $C_3$ moves away from $C_2$
3. $C_1$ and $C_3$ move with equal speeds towards $C_2$
4. $C_1$ moves away from $C_2$ and $C_3$ moves towards $C_2$

Question Type : **MCQ**
Question ID : **444792190**
Option 1 ID : **444792653**
Option 2 ID : **444792654**
Option 3 ID : **444792652**
Option 4 ID : **444792655**
Status : **Answered**
Chosen Option : **4**

**Q.43**

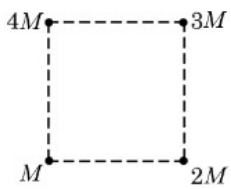

Net gravitational force at the center of a square is found to be $F_1$ when four particles having mass $M$, $2M$, $3M$ and $4M$ are placed at the four corners of the square as shown in figure and it is $F_2$ when the positions of $3M$ and $4M$ are interchanged. The ratio $\frac{F_1}{F_2}$ is $\frac{\alpha}{\sqrt{5}}$. The value of $\alpha$ is _____.

**Options**
1. $3$
2. $2\sqrt{5}$
3. $1$
4. $2$

Question Type : **MCQ**
Question ID : **444792180**
Option 1 ID : **444792615**
Option 2 ID : **444792614**
Option 3 ID : **444792612**
Option 4 ID : **444792613**
Status : **Answered**
Chosen Option : **2**

**Q.44** Consider an equilateral prism (refractive index $\sqrt{2}$). A ray of light is incident on its one surface at a certain angle $i$. If the emergent ray is found to graze along the other surface then the angle of refraction at the incident surface is close to _____.

**Options**
1. $15°$
2. $30°$
3. $40°$
4. $20°$

Question Type : **MCQ**
Question ID : **444792192**
Option 1 ID : **444792660**
Option 2 ID : **444792661**
Option 3 ID : **444792663**
Option 4 ID : **444792662**
Status : **Answered**
Chosen Option : **3**

**Q.45** A thin convex lens of focal length 5 cm and a thin concave lens of focal length 4 cm are combined together (without any gap) and this combination has magnification $m_1$ when an object is placed 10 cm before the convex lens. Keeping the positions of convex lens and object undisturbed a gap of 1 cm is introduced between the lenses by moving the concave lens away, which lead to a change in magnification of total lens system to $m_2$. The value of $\left|\frac{m_1}{m_2}\right|$ is _____.

**Options**
1. $\frac{3}{2}$
2. $\frac{5}{27}$
3. $\frac{5}{9}$
4. $\frac{25}{27}$

Question Type : **MCQ**
Question ID : **444792191**
Option 1 ID : **444792659**
Option 2 ID : **444792658**
Option 3 ID : **444792656**
Option 4 ID : **444792657**
Status : **Answered**
Chosen Option : **2**

Section : **Physics Section B**

**Q.46** Inductance of a coil with $10^4$ turns is 10 mH and it is connected to a dc source of 10 V with internal resistance of 10 Ω. The energy density in the inductor when the current reaches $\left(\frac{1}{e}\right)$ of its maximum value is $\alpha\pi \times \frac{1}{e^2}$ J / m$^3$. The value of α is _____.

($\mu_0 = 4\pi \times 10^{-7}$ Tm/A).

Given Answer : --

Question Type : **SA**
Question ID : **444792198**
Status : **Not Answered**

**Q.47** A circular disc has radius $R_1$ and thickness $T_1$. Another circular disc made of the same material has radius $R_2$ and thickness $T_2$. If the moment of inertia of both discs are same and $\frac{R_1}{R_2} = 2$ then $\frac{T_1}{T_2} = \frac{1}{\alpha}$. The value of α is _____.

Given Answer : **2**

Question Type : **SA**
Question ID : **444792196**
Status : **Answered**

**Q.48** A parallel beam of light travelling in air (refractive index 1.0) is incident on a convex spherical glass surface of radius of curvature 50 cm. Refractive index of glass is 1.5. The rays converge to a point at a distance $x$ cm from the centre of the curvature of the spherical surface. The value of $x$ is _____ cm.

Given Answer : **25**

Question Type : **SA**
Question ID : **444792200**
Status : **Answered**

**Q.49**

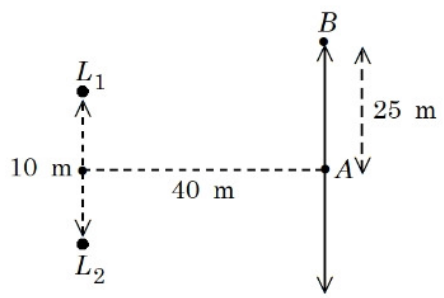

Two loudspeakers ($L_1$ and $L_2$) are placed with a separation of 10 m, as shown in figure. Both speakers are fed with an audio input signal of same frequency with constant volume. A voice recorder, initially at point $A$, at equidistance to both loud speakers, is moved by 25 m along the line $AB$ while monitoring the audio signal. The measured signal was found to undergo 10 cycles of minima and maxima during the movement. The frequency of the input signal is _____Hz
(Speed of sound in air is 324 m/s and $\sqrt{5} = 2.23$)

Given --
Answer :

Question Type : **SA**
Question ID : **444792197**
Status : **Not Answered**

**Q.50** The electric field of a plane electromagnetic wave, travelling in an unknown non-magnetic medium is given by,

$E_y = 20 \sin(3 \times 10^6 x - 4.5 \times 10^{14} t)$ V/m
(where $x$, t and other values have S.I. units). The dielectric constant of the medium is _____
(speed of light in free space is $3 \times 10^8$ m/s)

Given --
Answer :

Question Type : **SA**
Question ID : **444792199**
Status : **Not Answered**

Section : **Chemistry Section A**

**Q.51** Two p-block elements X and Y form fluorides of the type $EF_3$. The fluoride compound $XF_3$ is a Lewis acid and $YF_3$ is a Lewis base. The hybridizations of the central atoms of $XF_3$ and $YF_3$ respectively are

**Options**
1. Both $sp^2$
2. $sp^2$ and $sp^3$
3. $sp^3$ and $sp^2$
4. Both $sp^3$

Question Type : **MCQ**
Question ID : **444792209**
Option 1 ID : **444792713**
Option 2 ID : **444792716**
Option 3 ID : **444792715**
Option 4 ID : **444792714**
Status : **Answered**
Chosen Option : **3**

**Q.52** The correct order of reactivity of $CH_3Br$ in methanol with the following nucleophiles is

$F^-$, $I^-$, $C_2H_5O^-$ and $C_6H_5O^-$

**Options**
1. $I^- > C_2H_5O^- > F^- > C_6H_5O^-$
2. $I^- > C_2H_5O^- > C_6H_5O^- > F^-$
3. $I^- > C_6H_5O^- > F^- > C_2H_5O^-$
4. $I^- > F^- > C_6H_5O^- > C_2H_5O^-$

Question Type : **MCQ**
Question ID : **444792214**
Option 1 ID : **444792736**
Option 2 ID : **444792735**
Option 3 ID : **444792734**
Option 4 ID : **444792733**
Status : **Answered**
Chosen Option : **4**

Q.53 In the reaction,

$$2Al(s) + 6HCl(aq) \rightarrow 2Al^{3+}(aq) + 6Cl^{-}(aq) + 3H_2(g)$$

Options
1. 12 L HCl(aq) is consumed for every 6L $H_2(g)$ produced.
2. 33.6 L $H_2(g)$ is produced regardless of temperature and pressure for every mole of Al that reacts.
3. 67.2 L $H_2(g)$ at STP is produced for every mole of Al that reacts.
4. 11.2 L $H_2(g)$ at STP is produced for every mole of HCl consumed.

Question Type : **MCQ**
Question ID : **444792201**
Option 1 ID : **444792681**
Option 2 ID : **444792682**
Option 3 ID : **444792683**
Option 4 ID : **444792684**
Status : **Answered**
Chosen Option : **1**

Q.54

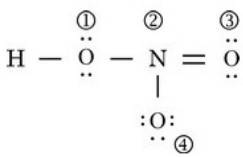

The formal charges on the atoms marked as (1) to (4) in the Lewis representation of $HNO_3$ molecule respectively are

Options
1. 0, −1, 0, +1
2. +1, 0, 0, −1
3. 0, +1, 0, −1
4. 0, 0, −1, +1

Question Type : **MCQ**
Question ID : **444792203**
Option 1 ID : **444792690**
Option 2 ID : **444792692**
Option 3 ID : **444792689**
Option 4 ID : **444792691**
Status : **Answered**
Chosen Option : **1**

Q.55 Match the **LIST-I** with **LIST-II**

| | **List-I Reagents** | | **List-II Name of Reaction involving carbonyl compounds** |
|---|---|---|---|
| A. | $NH_2 - NH_2$, KOH | I. | Tollen's Test |
| B. | $Ag(NH_3)_2OH$ | II. | Clemmensen Reduction |
| C. | Aq. $CuSO_4$, Sodium Potassium tartarate, KOH | III. | Wolff - Kishner Reduction |
| D. | Zn - Hg, HCl | IV. | Fehling's Test |

Choose the ***correct*** answer from the options given below:

Options
1. A-IV, B-III, C-II, D-I
2. A-III, B-IV, C-I, D-II
3. A-III, B-I, C-IV, D-II
4. A-II, B-I, C-IV, D-III

Question Type : **MCQ**
Question ID : **444792218**
Option 1 ID : **444792749**
Option 2 ID : **444792752**
Option 3 ID : **444792750**
Option 4 ID : **444792751**
Status : **Answered**
Chosen Option : **3**

Q.56 Given below are two statements:

**Statement I:** The Henry's law constant $K_H$ is constant with respect to variations in solution's concentration over the range for which the solution is ideally dilute.

**Statement II:** $K_H$ does not differ for the same solute in different solvents.

In the light of the above statements, choose the ***correct*** answer from the options given below

Options
1. Both Statement I and Statement II are false
2. Statement I is true but Statement II is false
3. Both Statement I and Statement II are true
4. Statement I is false but Statement II is true

Question Type : **MCQ**
Question ID : **444792205**
Option 1 ID : **444792698**
Option 2 ID : **444792699**
Option 3 ID : **444792697**
Option 4 ID : **444792700**
Status : **Answered**
Chosen Option : **3**

Q.57 Given below are two statements:

**Statement I:** Phenol on treatment with $CHCl_3$/aq. KOH under refluxing condition, followed by acidification produces *p*-hydroxy benzaldehyde as the major product and *o*-hydroxy benzaldehyde as the minor product.

**Statement II:** The mixture of *p*-hydroxybenzaldehyde and *o*-hydroxybenzaldehyde can be easily separated through steam distillation.

In the light of the above statements, choose the ***correct*** answer from the options given below

Options
1. Statement I is false but Statement II is true
2. Statement I is true but Statement II is false
3. Both Statement I and Statement II are true
4. Both Statement I and Statement II are false

Question Type : **MCQ**
Question ID : **444792213**
Option 1 ID : **444792732**
Option 2 ID : **444792731**
Option 3 ID : **444792729**
Option 4 ID : **444792730**
Status : **Answered**
Chosen Option : **1**

**Q.58** Consider a solution of $CO_2(g)$ dissolved in water in a closed container.

Which one of the following plots correctly represents variation of log (partial pressure of $CO_2$ in vapour phase above water) [$y$-axis] with log (mole fraction of $CO_2$ in water) [$x$-axis] at 25°C?

**Options**

1.
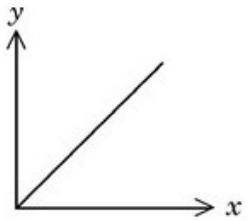


2.
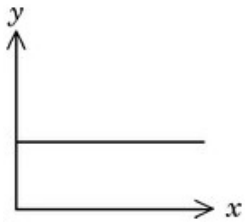


3.
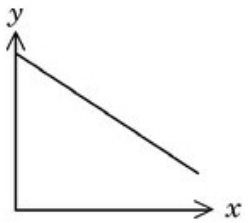


4.
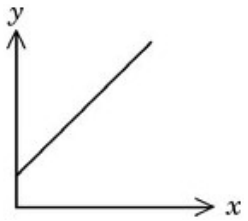


Question Type : **MCQ**
Question ID : **444792206**
Option 1 ID : **444792701**
Option 2 ID : **444792704**
Option 3 ID : **444792702**
Option 4 ID : **444792703**
Status : **Answered**
Chosen Option : **4**

**Q.59**

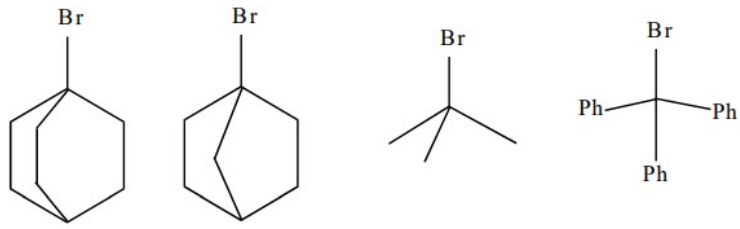

The correct order of the rate of reaction of the following reactants with nucleophile by $S_N1$ mechanism is :
(Given : Structures I and II are rigid)

(I) (II) (III) (IV)

**Options**
1. I < II < III < IV
2. IV < III < II < I
3. III < I < II < IV
4. II < I < III < IV

Question Type : **MCQ**
Question ID : **444792216**
Option 1 ID : **444792742**
Option 2 ID : **444792743**
Option 3 ID : **444792741**
Option 4 ID : **444792744**
Status : **Answered**
Chosen Option : **2**

**Q.60** Given below are two statements:

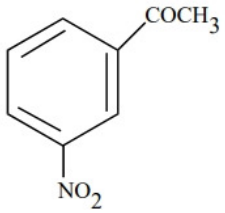

**Statement I:** Benzene is nitrated to give nitrobenzene, which on further treatment with $CH_3COCl$ / $AlCl_3$ will give

**Statement II:** $-NO_2$ group is a *m*-directing, and deactivating group.

In the light of the above statements, choose the ***most appropriate*** answer from the options given below

**Options**
1. Both Statement I and Statement II are incorrect
2. Statement I is correct but Statement II is incorrect
3. Both Statement I and Statement II are correct
4. Statement I is incorrect but Statement II is correct

Question Type : **MCQ**
Question ID : **444792215**
Option 1 ID : **444792738**
Option 2 ID : **444792739**
Option 3 ID : **444792737**
Option 4 ID : **444792740**
Status : **Not Answered**
Chosen Option : **--**

**Q.61** Given below are two statements:

**Statement I:** Sucrose is dextrorotatory. However, sucrose upon hydrolysis gives a solution having mixture of products. This solution shows laevorotation.

**Statement II:** Hydrolysis of sucrose gives glucose and fructose. Since the laevorotation of glucose is more than the dextrorotation of fructose, the resulting solution becomes laevorotatory.

In the light of the above statements, choose the ***correct*** answer from the options given below

**Options**
1. Both Statement I and Statement II are false
2. Both Statement I and Statement II are true
3. Statement I is false but Statement II is true
4. Statement I is true but Statement II is false

Question Type : **MCQ**
Question ID : **444792220**
Option 1 ID : **444792758**
Option 2 ID : **444792757**
Option 3 ID : **444792760**
Option 4 ID : **444792759**
Status : **Not Answered**
Chosen Option : **--**

**Q.62** $A \rightarrow$ product (First order reaction).
Three sets of experiment were performed for a reaction under similar experimental conditions:

Run 1 $\Rightarrow$ 100 mL of 10 M solution of reactant A

Run 2 $\Rightarrow$ 200 mL of 10 M solution of reactant A

Run 3 $\Rightarrow$ 100 mL of 10 M solution of reactant A + 100 mL of $H_2O$ added.

The correct variation of rate of reaction is

**Options**
1. Run 3 < Run 1 = Run 2
2. Run 1 = Run 2 = Run 3
3. Run 1 < Run 2 < Run 3
4. Run 3 < Run 1 < Run 2

Question Type : **MCQ**
Question ID : **444792208**
Option 1 ID : **444792710**
Option 2 ID : **444792709**
Option 3 ID : **444792712**
Option 4 ID : **444792711**
Status : **Answered**
Chosen Option : **1**

Q.63 Given below are two statements:

**Statement I:** The halogen that makes longest bond with hydrogen in HX, has the smallest covalent radius in its group.

**Statement II:** A group 15 element's hydride $EH_3$ has the lowest boiling point among corresponding hydrides of other group 15 elements. The maximum covalency of that element E is 4.

In the light of the above statements, choose the ***correct*** answer from the options given below

Options
1. Both Statement I and Statement II are true
2. Both Statement I and Statement II are false
3. Statement I is false but Statement II is true
4. Statement I is true but Statement II is false

Question Type : **MCQ**
Question ID : **444792210**
Option 1 ID : **444792717**
Option 2 ID : **444792718**
Option 3 ID : **444792720**
Option 4 ID : **444792719**
Status : **Answered**
Chosen Option : **3**

Q.64 The energy required by electrons, present in the first Bohr orbit of hydrogen atom to be excited to second Bohr orbit is _____ J $mol^{-1}$ .

Given: $R_H = 2.18 \times 10^{-11}$ ergs.

Options
1. $1.635 \times 10^{-18}$
2. $9.835 \times 10^{12}$
3. $9.835 \times 10^{5}$
4. $1.635 \times 10^{-11}$

Question Type : **MCQ**
Question ID : **444792202**
Option 1 ID : **444792688**
Option 2 ID : **444792687**
Option 3 ID : **444792686**
Option 4 ID : **444792685**
Status : **Answered**
Chosen Option : **4**

**Q.65** Match the **LIST-I** with **LIST-II**

| | **List-I** **Thermodynamic Process** | | **List-II** **Magnitude in kJ** |
|---|---|---|---|
| A. | Work done in reversible, isothermal expansion of 2 mol of ideal gas from 2 $dm^3$ to 20 $dm^3$ at 300 K. | I. | 4 |
| B. | Work done in irreversible isothermal expansion of 1 mol ideal gas from 1 $m^3$ to 3 $m^3$ at 300 K against a constant pressure of 3kPa. | II. | 11.5 |
| C. | Change in internal energy for adiabatic expansion of a 1 mol ideal gas with change of temperature = 320 K and $\bar{C}_V = \frac{3}{2}R$. | III. | 6 |
| D. | Change in enthalpy at constant pressure of 1 mol ideal gas with change of temperature = 337 K and $\bar{C}_p = \frac{5}{2}R$. | IV. | 7 |

Choose the ***correct*** answer from the options given below:

**Options**
1. A-II, B-III, C-I, D-IV
2. A-III, B-II, C-IV, D-I
3. A-II, B-I, C-III, D-IV
4. A-I, B-II, C-III, D-IV

Question Type : **MCQ**
Question ID : **444792204**
Option 1 ID : **444792693**
Option 2 ID : **444792696**
Option 3 ID : **444792694**
Option 4 ID : **444792695**
Status : **Answered**
Chosen Option : **3**

Q.66 As compared with chlorocyclohexane, which of the following statements correctly apply to chlorobenzene?

A. The magnitude of negative charge is more on chlorine atom.
B. The C – Cl bond has partial double bond character.
C. C – Cl bond is less polar.
D. C – Cl bond is longer due to repulsion between delocalised electrons of the aromatic ring and lone pairs of electrons of chlorine.
E. The C – Cl bond is formed using $sp^2$ hybridised orbital of carbon.

Choose the correct answer from the options given below:

Options
1. B, C and D Only
2. B, C and E Only
3. A, D and E Only
4. A, C and E Only

Question Type : **MCQ**
Question ID : **444792217**
Option 1 ID : **444792747**
Option 2 ID : **444792745**
Option 3 ID : **444792746**
Option 4 ID : **444792748**
Status : **Answered**
Chosen Option : **3**

**Q.67** 'A' is a neutral organic compound (M. F : $C_8H_9ON$). On treatment with aqueous $Br_2/HO^{(-)}$, 'A' forms a compound 'B' which is soluble in dilute acid. 'B' on treatment with aqueous $NaNO_2$ / HCl (0-5 °C) produces a compound 'C' which on treatment with CuCN/NaCN produces 'D'. Hydrolysis of 'D' produces 'E' which is also obtainable from the hydrolysis of 'A'. 'E' on treatment with acidified $KMnO_4$ produces 'F'. 'F' contains two different types of hydrogen atoms. The structure of 'A' is

**Options**

1. 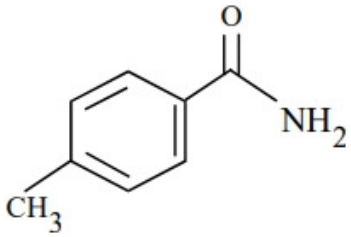


2. 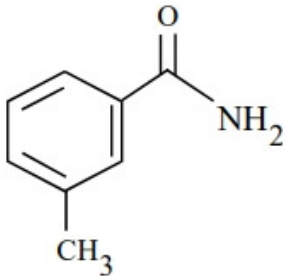


3. 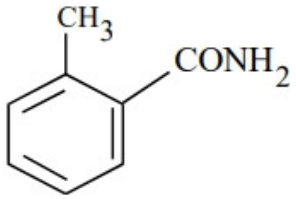


4. 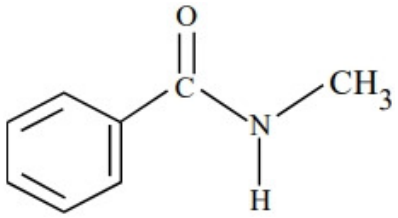


Question Type : **MCQ**
Question ID : **444792219**
Option 1 ID : **444792754**
Option 2 ID : **444792756**
Option 3 ID : **444792755**
Option 4 ID : **444792753**
Status : **Answered**
Chosen Option : **4**

**Q.68** A 'p'-block element (E) and hydrogen form a binary cation $(EH_x)^+$, while $EH_3$ on treatment with $K_2HgI_4$ in alkaline medium gives a precipitate of basic mercury(II)amido-iodine. Given below are first ionisation enthalpy values (kJ $mol^{-1}$) for first element each from group 13, 14, 15 and 16. Identify the correct first ionisation enthalpy value for element E.

**Options**
1. 1402
2. 1312
3. 801
4. 1086

Question Type : **MCQ**
Question ID : **444792207**
Option 1 ID : **444792707**
Option 2 ID : **444792708**
Option 3 ID : **444792705**
Option 4 ID : **444792706**
Status : **Not Answered**
Chosen Option : **--**

**Q.69** A first row transition metal (M) does not liberate $H_2$ gas from dilute HCl. 1 mol of aqueous solution of $MSO_4$ is treated with excess of aqueous KCN and then $H_2S(g)$ is passed through the solution. The amount of MS (metal sulphide) formed from the above reaction is _____ mol.

**Options**
1. 2
2. 3
3. 1
4. 0

Question Type : **MCQ**
Question ID : **444792211**
Option 1 ID : **444792722**
Option 2 ID : **444792721**
Option 3 ID : **444792724**
Option 4 ID : **444792723**
Status : **Answered**
Chosen Option : **3**

**Q.70** Consider the transition metal ions $Mn^{3+}$, $Cr^{3+}$, $Fe^{3+}$ and $Co^{3+}$ and all form low spin octahedral complexes. The correct decreasing order of unpaired electrons in their respective d-orbitals of the complexes is

**Options**
1. $Cr^{3+} > Fe^{3+} > Co^{3+} > Mn^{3+}$
2. $Mn^{3+} > Fe^{3+} > Co^{3+} > Cr^{3+}$
3. $Cr^{3+} > Mn^{3+} > Fe^{3+} > Co^{3+}$
4. $Fe^{3+} > Co^{3+} > Mn^{3+} > Cr^{3+}$

Question Type : **MCQ**
Question ID : **444792212**
Option 1 ID : **444792725**
Option 2 ID : **444792726**
Option 3 ID : **444792728**
Option 4 ID : **444792727**
Status : **Answered**
Chosen Option : **1**

Section : **Chemistry Section B**

**Q.71** The cycloalkene (X) on bromination consumes one mole of bromine per mole of (X) and gives the product (Y) in which C:Br ratio is 3:1. The percentage of bromine in the product (Y) is _____%. (Nearest integer)

(Given : molar mass in g $mol^{-1}$ H : 1, C : 12, O : 16, Br : 80)

Given Answer : --

Question Type : **SA**
Question ID : **444792224**
Status : **Not Answered**

**Q.72** Consider the following electrochemical cell at 298K

$Pt|\ HSnO_2^-(aq)\ |\ Sn(OH)_6^{2-}(aq)\ |\ OH^-(aq)\ |\ Bi_2O_3(s)\ |\ Bi\ (s).$

If the reaction quotient at a given time is $10^6$, then the cell EMF ($E_{cell}$) is _____ $\times 10^{-1}$ V (Nearest integer).

Given the standard half-cell reduction potential as

$$E^\circ_{Bi_2O_3/Bi,OH^-} = -0.44\,V \text{ and } E^\circ_{Sn(OH)_6^{2-}/HSnO_2^-,OH^-} = -0.90\,V$$

Given Answer : **4**

Question Type : **SA**
Question ID : **444792222**
Status : **Answered**

**Q.73** Dissociation of a gas $A_2$ takes place according to the following chemical reaction. At equilibrium, the total pressure is 1 bar at 300K.

$A_2(g) \rightleftharpoons 2A(g)$

The standard Gibbs energy of formation of the involved substances has been provided below:

| Substance | $\Delta G_f^\circ$ / kJ mol$^{-1}$ |
|---|---|
| $A_2$ | −100.00 |
| A | −50.832 |

The degree of dissociation of $A_2(g)$ is given by $(x \times 10^{-2})^{1/2}$ where $x$ = _____. (Nearest integer).

[Given: R = 8 J mol$^{-1}$ K$^{-1}$, log 2 = 0.3010, log 3 = 0.48]

Assume degree of dissociation is not negligible.

Given Answer : --

Question Type : **SA**
Question ID : **444792221**
Status : **Not Answered**

**Q.74** The temperature at which the rate constants of the given below two gaseous reactions become equal is _____ K. (Nearest integer)

$$X \longrightarrow Y \qquad k_1 = 10^6 e^{\frac{-30000}{T}}$$

$$P \longrightarrow Q \qquad k_2 = 10^4 e^{\frac{-24000}{T}}$$

Given: ln 10 = 2.303

Given Answer : --

Question Type : **SA**
Question ID : **444792223**
Status : **Not Answered**

**Q.75** Sodium fusion extract of an organic compound (Y) with $CHCl_3$ and chlorine water gives violet color to the $CHCl_3$ layer. 0.15g of (Y) gave 0.12 g of the silver halide precipitate in Carius method. Percentage of halogen in the compound (Y) is _____. (Nearest integer)

(Given : molar mass g $mol^{-1}$ C : 12, H : 1, Cl : 35.5, Br : 80, I : 127)

Given Answer : --

Question Type : **SA**
Question ID : **444792225**
Status : **Not Answered**

"