Q.3

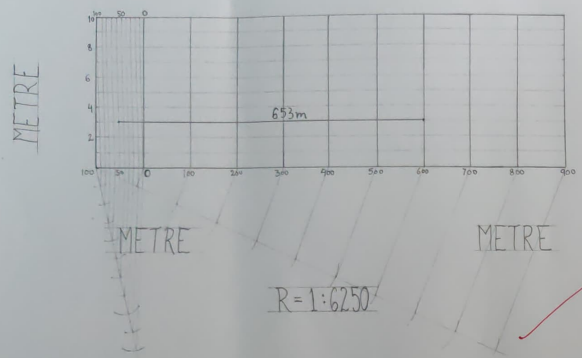

Given - RF = 1 : 6250 ML = 1Km

$LOS = RF \times ML = \frac{1}{6250} \times 1 \times 10^5 = 16cm$

Q.1

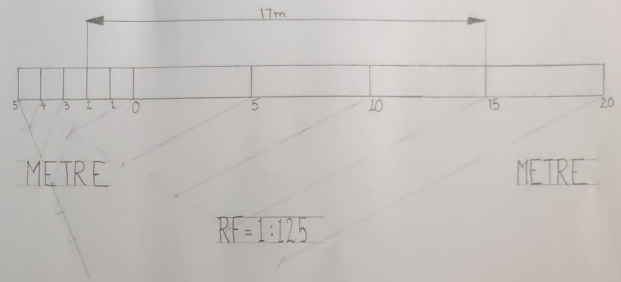

Given - DL = 3.2cm AL = 4m ML = 25m

$RF = \frac{DL}{AL_{(in\ cm)}} = \frac{3.2cm}{400cm} = \frac{1}{125}$

RF = 1 : 125

$LOS = RF \times ML_{(in\ cm)} = \frac{1}{125} \times 25 \times 10^5 = 20cm$

Q.4

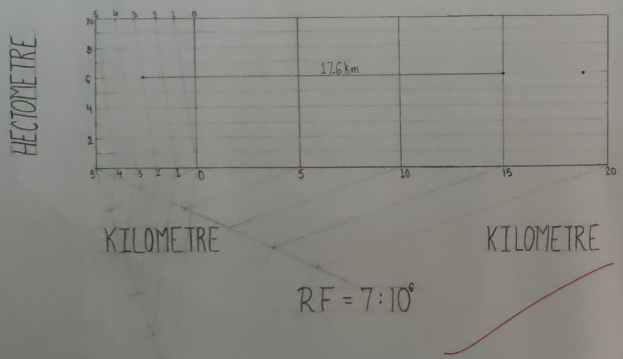

Given - DL = 14cm AL = 20Km ML = 25Km

$RF = \frac{DL}{AL} = \frac{14}{20 \times 10^5} = \frac{7}{10^6}$

$LOS = RF \times ML = \frac{7}{10^6} \times 25 \times 10^5 = 17.5cm$

Q.2

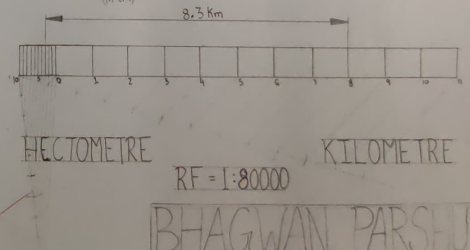

Given ~ DL = 45cm AL = 36km ML = 12km

$RF = \frac{DL}{AL_{(in\ cm)}} = \frac{45\ cm}{36 \times 10^5 cm} = \frac{1}{80000}$

$LOS = RF \times ML_{(in\ cm)} = \frac{1}{80000} \times 12 \times 10^5 = 15cm$

05/05

BHAGWAN PARSHURAM INSTITUTE OF TECHNOLOGY NEW DELHI	NAME VINAYAK SAHU
	ROLL NO
	CLASS A
	BRANCH CSE
	DATE
	CHECKED BY
SCALE 1:1 SCALES	DRAWING NUMBER - 2

SINGLE STROKE LETTERS

ABCDEFGHIJKLMNOPQRSTUVW

XYZ 0123456789

abcdefghijklmnopqrstuvwxyz

ABCDEFGHIJKLMNOPQRSTUVWXYZ

abcdefghijklmnopqrstuvwxyz

123456789

DOUBLE STROKE LETTERS

ABCDEFGHIJKLMNOPQ

RSTUVWXYZ

1234567890

	Line	Description	Genral Application
A	———	Continuous Thick	A1 Visible outlines A2 Visible Edges
B	———	Continuous Thin (straight or Curved)	B1 Imaginary lines of intersection B2 Dimension Lines B3 Projection Lines B4 Leader Lines B5 Hatching Lines B6 Outlines of revolved sections in place. B7 Short Centre Lines
C	~~~~~~~~	Continuous Thin Free hand	C1 Limits of partial or interrupted views and sections, if the limit is not a chain thin
D	—/\/\/—	Continuous Thin with zigzags	D1 Long Break Line
E	— — — — —	Dashed Thick	E1 Hidden outlines E2 Hidden Edges
F	- - - - - - - -	Dashed Thin	F1 Hidden outlines F2 Hidden Edges
G	——— — ———	Chain Thin	G1 Centre Lines G2 Lines of Symmetry G3 Trajectories
H	——— — ———	Chain Thin, Thick at end change of direction	H1 Cutting Planes
J	— — ——— — —	Chain Thick	J1 Indication of lines or surfaces to which a special requirement applies
K	- - - ——— - - -	Chain Thin Double Dashed	K1 Outlines of Adjacent parts K2 Alternative or Extreme position of movable parts K3 Centroidal Lines K4 Initial outlines prior to forming K5 Parts situated in front of the cutting plane

05/05

Bhatt 17/02/22

BHAGWAN PARSHURAM INSTITUTE OF TECHNOLOGY NEW DELHI

SCALE 1:1 TYPES OF LINES AND LETTERING

NAME VINAYAK SAHU
ROLL NO.
CLASS A
BRANCH CSE
DATE
CHECKED BY

DRAWING NO.1

Q.3

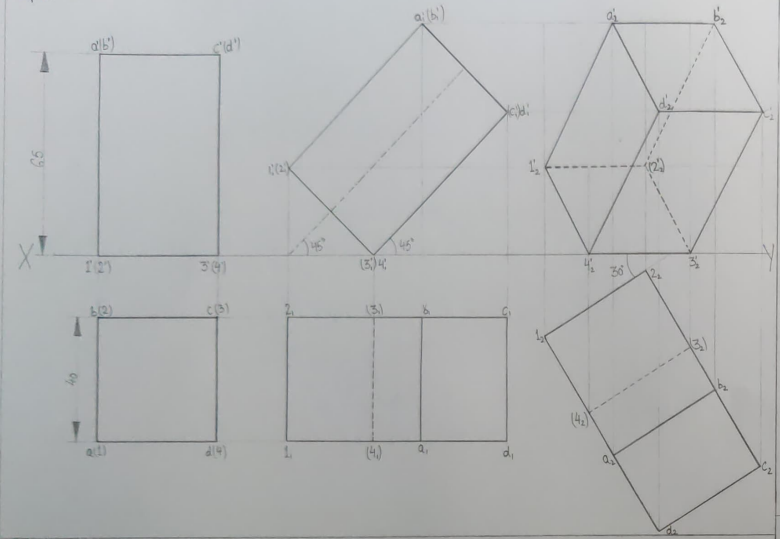

Q.1

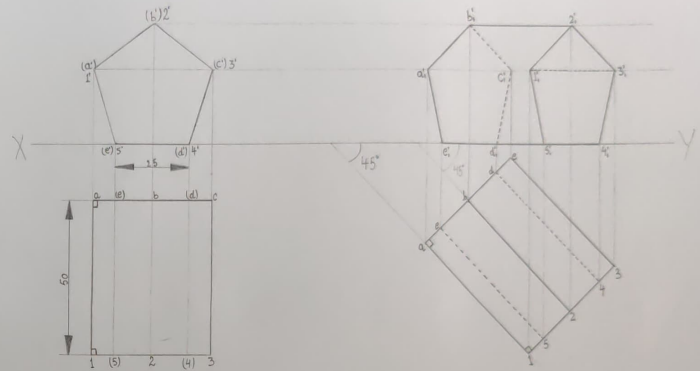

Q.4

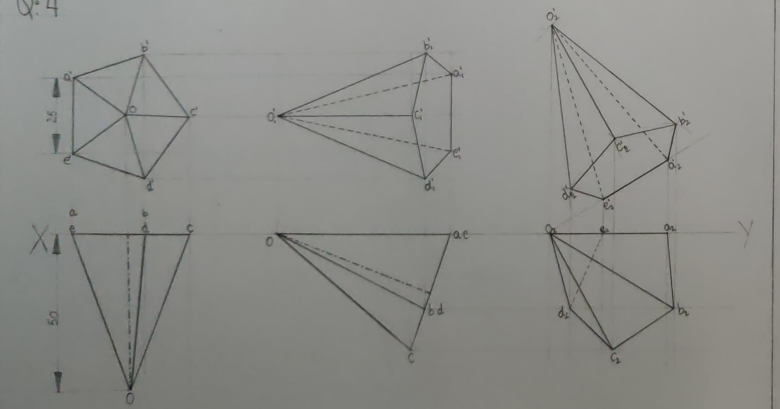

Q.2

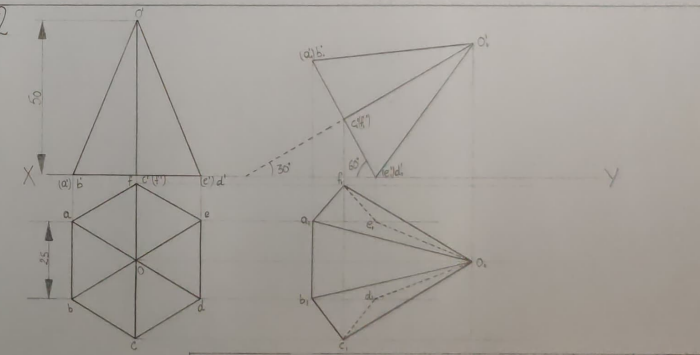

BHAGWAN PARSHURAM INSTITUTE OF TECHNOLOGY NEW DELHI	NAME	VINAYAK
	ROLL NO	
	CLASS	1st YEAR A
	BRANCH	CSE
	DATE	
	CHECKEDBY	
SCALE:1:1 PROJECTION OF SOLIDS		DRAWING NUMBER-7

Q.1

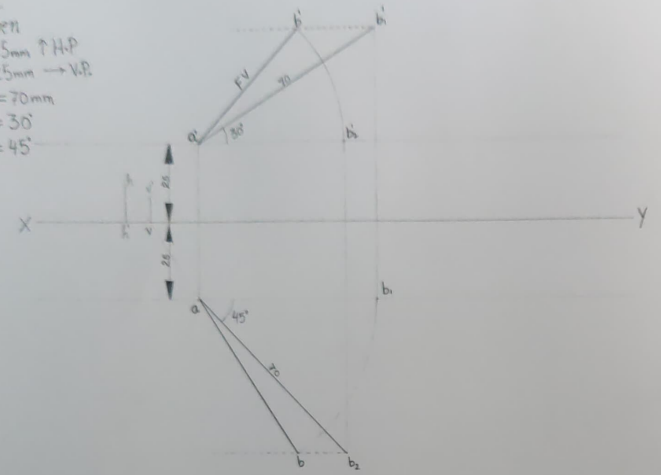

Given
A: 25mm ↑ H.P
25mm → V.P.
TL = 70mm
θ = 30°
ϕ = 45°

Q.3

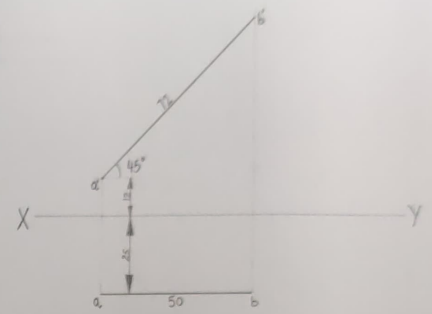

Given A: 12mm ↑ H.P.
25mm → V.P.
θ = 45°
|| to V.P.
ab = 50mm

Result
T.L. = 72mm

Q.2

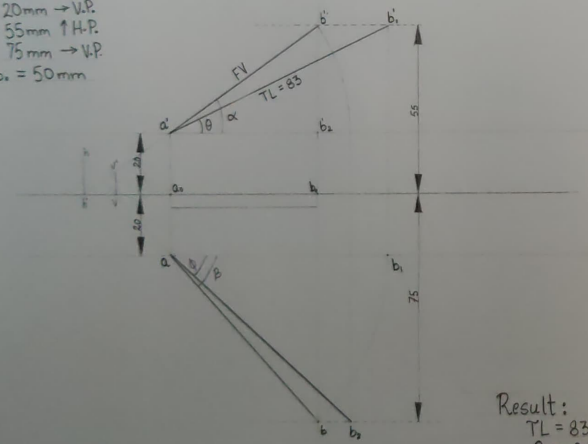

Given A: 20mm ↑ H.P.
20mm → V.P.
B: 55mm ↑ H.P.
75mm → V.P.
a_0b_0 = 50mm

Result:
TL = 83mm
θ = 26°
ϕ = 41°

Q.4

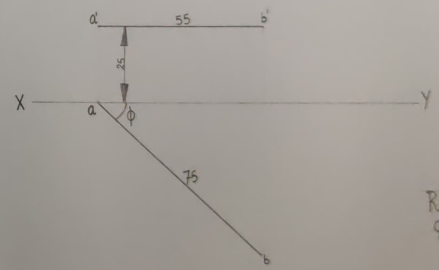

Given A: 25mm ↑ H.P.
T.L. = 75mm
a'b' = 55mm

Result
ϕ = 41°

BHAGWAN PARSHURAM INSTITUTE OF TECHNOLOGY NEW DELHI	NAME	VINAYAK	
	ROLL NO.		
	CLASS	1st YEAR A	
	BRANCH	CSE	
	DATE		
	CHECKED BY		
SCALE 1:1	PROJECTION OF LINES	DRAWING NUMBER – 4	

Q.1

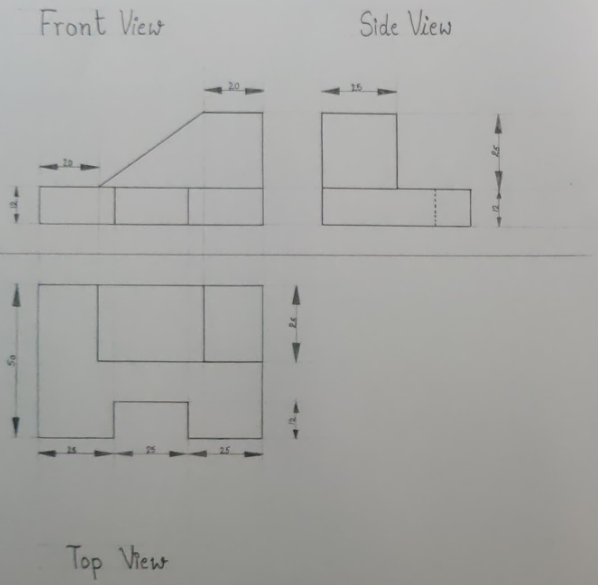

Q.2

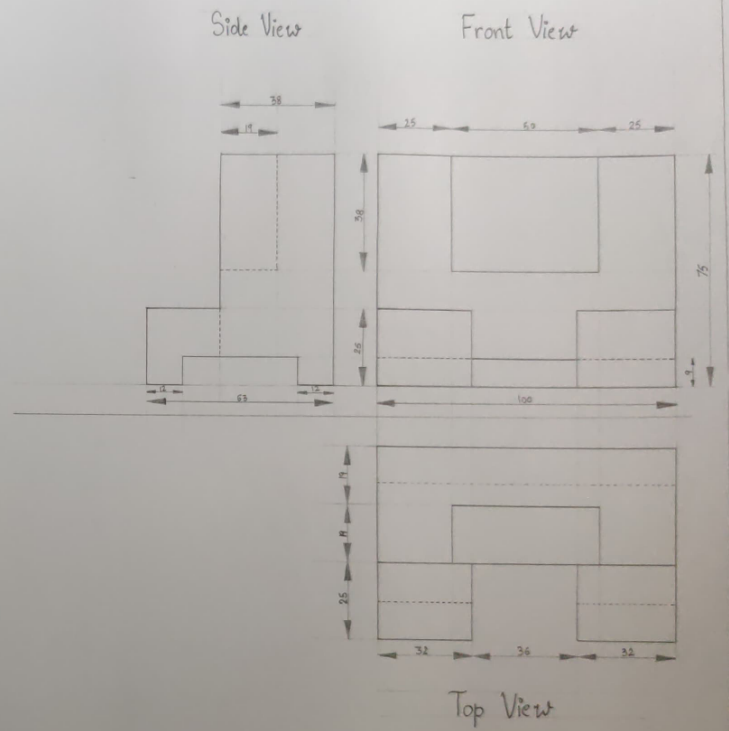

BHAGWAN PARSHURAM INSTITUTE OF TECHNOLOGY NEW DELHI	NAME VINAYAK	
	ROLL NO.	
	CLASS	1st YEAR A
	BRANCH	CSE
	DATE	
	CHECKED BY	
SCALE 1:1 ORTHOGONAL PROJECTION	DRAWING NUMBER-5	

Q.1

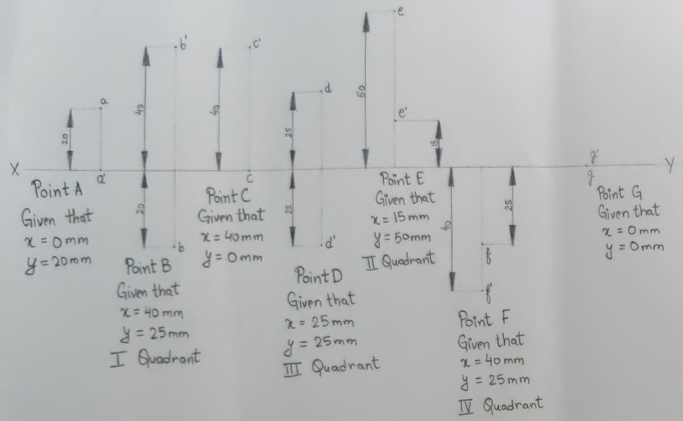

Q.4

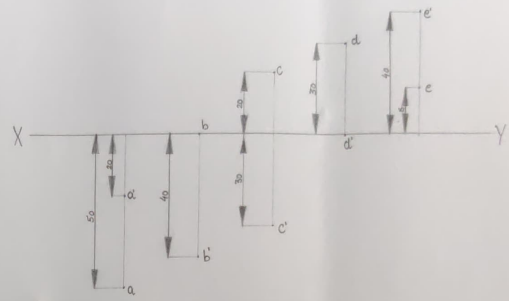

Point A is 20mm below HP and 50 mm in front of V.P. (IV Quadrant)
Point B is 40mm below HP and on VP
Point C is 30mm below HP and 20mm behind V.P. (III Quadrant)
Point D is on the H.P and 30mm behind V.P
Point E is 40mm above HP and 15mm behind V.P. (II Quadrant)

Q.2

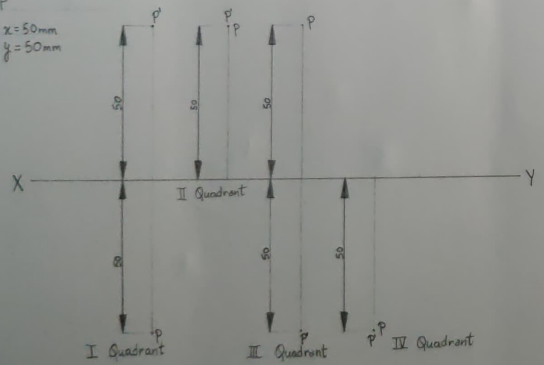

POINT P
Given that x = 50mm
y = 50mm

Q.3

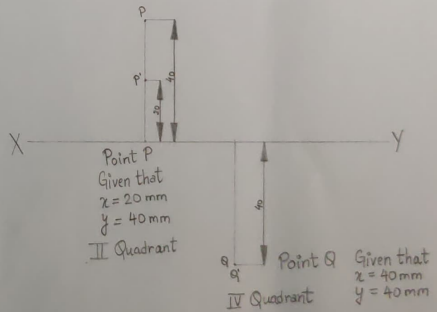

BHAGWAN PARSHURAM INSTITUTE OF TECHNOLOGY NEW DELHI	NAME	VINAYAK SAHU
	ROLL NO	
	CLASS	1st YEAR A
	BRANCH	CSE
	DATE	
	CHECKED BY	
SCALE 1:1 PROJECTION OF POINTS	DRAWING NUMBER - 3	