AP Calculus BC: Notes, Formulas, Equations, and Examples

Bryan Deng

May 29, 2022

Sections based off of College Board units.

Formatting may not be the best, this is just a study tool. (Still a work in progress.)

Units

Introduction **9**

1 Limits and Continuity **9**

1.1 Restrictions on Limits (IB) 10

1.2 Limits to Infinity 11

1.3 Asymptotes 11

1.4 Limit Properties 12

1.5 More Limit Properties (IB) 16

1.6 Solving Limits 16

1.7 More Methods to Solve Limits (IB) 18

1.8 Continuity 21

1.9 Properties of a Function Using Limits (IB) 22

1.10 Squeeze Theorem 24

1.11 Intermediate Value Theorem 26

2 Differentiation: Definition and Fundamental Properties **27**

2.1 Continuity and Differentiability 27

2.2 Derivative as a Limit 28

2.2.1 Secants and Tangents (IB) 28

2.2.2 Normal Lines (IB) 31

2.3 Differentiation Rules 32

2.3.1 Derivative of a constant 32

2.3.2 Constants in a function 32

2.3.3 Sum rule 32

2.3.4 Power Rule 33

2.3.5 Product Rule 33

2.3.6 Quotient Rule 33

2.3.7 Chain Rule 33

2.4 Exponential Functions 34

2.5 Logarithmic Functions 34

2.6 Trigonometric Functions 35

3 Differentiation: Composite, Implicit, and Inverse Functions 35

3.1 Implicit Differentiation 35

3.2 Inverse Functions 36

3.3 Inverse Trigonometric Functions 37

3.4 Higher Order Derivatives 39

4 Contextual Applications of Differentiation 40

4.1 Straight-line motion: position, velocity, and acceleration 40

4.2 Related Rates 41

4.3 Local Linearity and Approximation 44

4.4 L'Hôpital's Rule 46

5 Analytical Applications of Differentiation 48

5.1 Mean Value Theorem 48

5.2 Extreme Value Theorem 48

5.3 First Derivative Test, Second Derivative Test, and Candidates Test . . 49

5.3.1 Relative (Local) Extrema 49

5.3.2 Absolute (Global) Extrema 51

5.3.3 Concavity and Points of Inflection 52

5.4 Sketching Graphs and Derivatives of Functions 53

5.5 Solving Optimization Problems 53

5.6 Behaviors of Implicit Relations 57

6 Integration and Accumulation of Change 58

6.1 Riemann Sums 59

6.1.1 Types of Riemann Sums 59

6.1.2 Riemann Sums in Summation Notation 61

6.2 Definite Integrals 61

6.3 The Fundamental Theorem of Calculus 63

6.4 Antiderivatives and Integration Techniques 63

6.4.1 Reverse Power Rule 64

6.4.2 Reverse Power Rule Exception 64

6.4.3 Exponential Functions 64

6.4.4 Trigonometric Functions 65

6.4.5 Special Case Trigonometric Functions 65

6.4.6 Integration by Parts (Products) 65

6.4.7 u-Substitution 66

6.4.8 Partial Fractions 68

6.4.9 Other Integration Methods 69

6.5 Solving Definite Integrals 70

6.6 Determining Improper Integrals 70

7 Differential Equations **72**

7.1 Modelling Differential Equations 72

7.2 Slope Fields 74

7.3 Approximation Using Euler's Method 75

7.4 Separable Differential Equations 76

7.4.1 General Solutions 77

7.4.2 Particular Solutions 78

7.5 Exponential Model Equations 79

7.6 Logistic Growth Model Equations 82

8 Applications of Integration **84**

8.1 Average of a Function Over an Interval 84

8.2 Particle Motion (Position, Velocity and Acceleration) 85

8.3 Accumulation Problems 87

8.4 Area Between Curves 88

8.4.1 Curves as Functions of x 88

8.4.2 Curves as Functions of y 93

8.5 Volumes with Cross Sections 95

8.5.1 Square and Rectangle Cross Sections 95

8.5.2 Triangle and Semi-circle Cross Sections 96

8.5.3 Revolving Around Axis: Disc Method 97

8.5.4 Revolving Around Axis: Washer Method 98

8.6 Determining the Length of a Planar Curve 100

9 Parametric Equations, Polar Coordinates, and Vector-Valued Functions **101**

9.1 Derivatives of Parametric and Vector-Valued Functions 102

9.1.1 First Derivative 102

9.1.2 Higher Order Derivatives 102

9.2 Arc Lengths of Curves by Parametric Equations 103

9.3 Derivatives of Vector-Valued Functions 103

9.4 Motion Problems With Parametric and Vector-Valued Functions 104

9.5 Derivatives of Functions in Polar Coordinates 107

9.5.1 Tangent Lines in Polar Coordinates 107

9.6 Areas of Regions Bound by Polar Curves 109

9.6.1 Area Bound by a Single Polar Curve 109

9.6.2 Area Bound by Two Polar Curves 110

10 Infinite Sequences and Series **112**

10.1 Convergence and Divergence of Infinite Series 112

10.1.1 Partial Sums 112

10.2 Types of Series 114

10.2.1 Arithmetic Series 114

10.2.2 Geometric Series 114

10.2.3 P-Series 114

10.2.4 Harmonic Series 115

10.3 Convergence and Divergence Tests 115

10.3.1 Divergence Test 115

10.3.2 Integral Test for Convergence 115

10.3.3 Comparisson Test 115

10.3.4 Alternating Series Test 116

10.3.5 Ratio Test 116

10.3.6 Absolute vs Conditional Convergence 116

10.4 Power Series 117

10.4.1 Radius and Interval of Convergence 117

10.5 Taylor and Maclaurin Series 120

10.5.1 Lagrange Error Bound 120

10.5.2 Important Maclaurin Series 123

10.5.3 Function as a Geometric Sequence 123

10.6 Error Bounds of Convergent Infinite Series 124

10.6.1 Alternating Series Error Bound 124

Introduction

For a more AP focused guide, please refer to this. The current document has more material mixed in from the IB Math HL AA course.

Resources:

- College Board Website
- Khan Academy
- Math 24 (Quick explanations of topics)
- Practice Questions + Solutions
- BC Exam Syllabus (Not the most organized but good enough)

1 Limits and Continuity

The limit is when a given value approaches, or gets *really close* (infinitely) to another value. The standard notation for a limit:

$$\lim_{x \to c} f(x)$$

represents when x can approach c from either the left $(-)$ or the right $(+)$. By adding a sign superscript to the c, it means the x can only approach from that direction:

$$\lim_{x \to c^+} f(x)$$

Right-hand limit, x approaches c from values greater than c.

$$\lim_{x \to c^-} f(x)$$

Left-hand limit, x approaches c from values greater than c.

If the right-hand limit and the left-hand limit approach the same value, then the combined limit would also approach that value:

$$\left(\lim_{x \to c^-} = \lim_{x \to c^+} = x \right) \Rightarrow \left(\lim_{x \to c} = x \right)$$

Otherwise, if the two-sided limits are not equal to the same value, the limit of the entire function would *not exist*.

1.1 Restrictions on Limits (IB)

A limit must approach a real number.

$$\lim_{x \to c} f(x) = L \ , L \in \mathbb{R}$$

For example, $\lim_{x \to 0} \sqrt{x}$ does not exist, because the right and left-hand limits are not the same.

$$\lim_{x \to 0^-} \sqrt{x} \in \mathbb{P} \because \sqrt{-n} \ , n \in \mathbb{R}^+$$

$$\therefore \lim_{x \to 0^-} = \text{undefined}$$

$$\therefore \lim_{x \to 0} = \text{undefined}$$

1.2 Limits to Infinity

If a degree (the biggest exponent) of a polynomial is greater than or equal to 1, its limit as x approaches $\pm\infty$ will also be $\pm\infty$. This depends on the sign of the leading coefficient and the degree of the polynomial.

Example:

$$f(x) = 3x^3 - 7x^2 + 2$$
$$\lim_{x\to\infty} f(x) = \infty$$
$$\lim_{x\to-\infty} f(x) = -\infty$$

The degree of $f(x)$ is 3, and the leading coefficient is positive. The graph goes down to up from left to right.

With Fractions, just find whether the highest degree is in the numerator or the denominator. Numerator means ∞, denominator means 0.

1.3 Asymptotes

Sometimes functions can have asymptotes, either vertical or horizontal. In the case of vertical asymptotes, the limit would be *unbounded* as it approaches that x value.

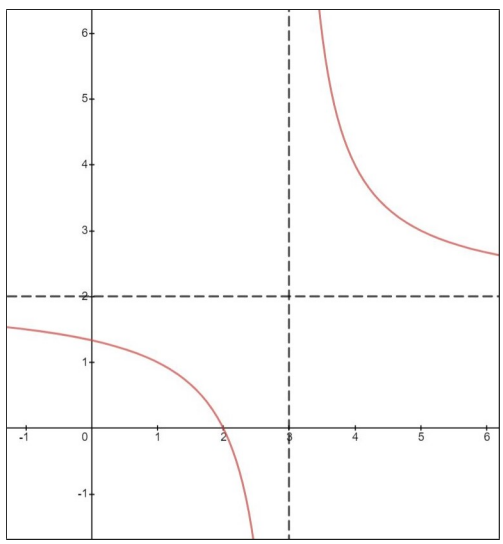

Figure 1: $f(x) = \frac{2x-4}{x-3}$

Example (Figure 1):

$$f(x) = \frac{2x-4}{x-3}$$
$$\lim_{x\to 3} f(x) = \text{undef}$$
$$\lim_{x\to 3^-} f(x) = -\infty$$
$$\lim_{x\to 3^+} f(x) = \infty$$

As with horizontal asymptotes, as x approaches $\pm\infty$, the limit would actually approach the horizontal asymptote. Although the y-value never actually touches the asymptote, the limit gets really close to the value, from both below and above.

Example: (also Figure 1):

$$f(x) = \frac{2x-4}{x-3}$$

$$\lim_{x\to\infty} f(x) = 2$$

$$\lim_{x\to-\infty} f(x) = 2$$

1.4 Limit Properties

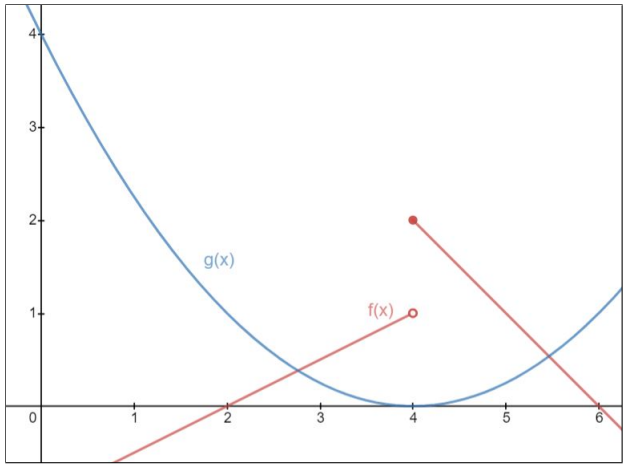

Figure 2

The limits of combined functions can be found by finding the limit of each of the individual functions, then applying the operations. All the following examples will be based on Figure 2.

- **Addition/Subtraction:**

When taking the limit of the sum or difference of multiple functions, it's the same thing as taking the sum or difference of each of the separate limits or each function.

$$\begin{aligned}
&\lim_{x\to 2}[f(x)+g(x)]\\
&=\lim_{x\to 2} f(x)+\lim_{x\to 2} g(x)\\
&=0+1\\
&=1
\end{aligned}$$

$$\begin{aligned}
&\lim_{x\to 2}[g(x)-f(x)]\\
&=\lim_{x\to 2} g(x)-\lim_{x\to 2} f(x)\\
&=1-0\\
&=1
\end{aligned}$$

$$\begin{aligned}
&\lim_{x\to 4}[f(x)+g(x)]\\
&=\lim_{x\to 4} f(x)+\lim_{x\to 4} g(x)\\
&=\text{undef}+0\\
&=\text{undef}
\end{aligned}$$

Note that in the above equation, because the right and left side limits of $f(x)$ are not the same, its limit is *undefined*. If just one of the functions has an undefined limit, the combined limit would also be undefined.

The extended Sum Rule:

$$\lim_{x\to c}[f_1(x)+\cdots+f_n(x)]=\lim_{x\to c} f_1(x)+\cdots+\lim_{x\to c} f_n(x).$$

- **Multiplication:**

  Multiplication of the limits of functions is quite straightforward.

$$
\begin{aligned}
&\lim_{x\to 2}[f(x)\cdot g(x)] \\
&= \lim_{x\to 2} f(x)\cdot \lim_{x\to 2} g(x) \\
&= 0\cdot 2 \\
&= 0
\end{aligned}
$$

  The same exception applies when one of the limits is *undefined*. This just makes the entire combined limit undefined.

  The extended Product Rule:

$$\lim_{x\to c}[f_1(x)f_2(x)\cdots f_n(x)] = \lim_{x\to c} f_1(x)\cdot \lim_{x\to c} f_2(x)\cdots f_n(x).$$

- **Division:**

  Division is once again basically the same as the other basic operations. There's only one exception, when the denominator is 0.

$$
\begin{aligned}
&\lim_{x\to 2}\frac{g(x)}{f(x)} \\
&= \frac{\lim_{x\to 2} g(x)}{\lim_{x\to 2} f(x)} \\
&= \frac{1}{0} \\
&= \text{undef}
\end{aligned}
$$

General quotient rule:

$$\lim_{x\to c}\frac{f(x)}{g(x)} = \frac{\lim_{x\to c} f(x)}{\lim_{x\to c} g(x)}, \quad \text{iff} \quad \lim_{x\to c} g(x) \neq 0$$

- **Composite Functions:**

  When working with limits of composite functions, it's the same thing as taking the limit of the inner function, then just evaluating the outer function normally.

$$\begin{aligned}
&\lim_{x\to 1} f\left(g(x)\right) \\
&= f\left(\lim_{x\to 1} g(x)\right) \\
&= f(2) \\
&= 0
\end{aligned}$$

  If the limit of the inner function is undefined, the entire equation would also be undefined.

$$\begin{aligned}
&\lim_{x\to 4} g\left(f(x)\right) \\
&= g\left(\lim_{x\to 4} f(x)\right) \\
&= g(\text{undef}) \\
&= \text{undef}
\end{aligned}$$

- **Other Theorems:**

  Given that $\lim f(x)$ and $\lim g(x)$ are both finite for all numbers, and C is a constant:

$$\lim kf(x) = k \lim f(x)$$

$$\lim_{x\to a} C = C$$

1.5 More Limit Properties (IB)

- **Limit of a constant:**

  A limit of any constant k to any value a would be equal to the constant.

$$\lim_{x \to a} k = k$$

- **Exponents of a limit:**

  The limit of a function to an exponent is equal to the entire limit raised to that exponent.

$$\lim_{x \to a} (f(x)^n) = \left(\lim_{x \to a} f(x)\right)^n$$

1.6 Solving Limits

The first thing to always try when solving limits is **direct substitution**. If this does not work (undefined limit, 0 as denominator, etc.), then algebraic manipulation

(factoring) is the next step.

$$
\begin{aligned}
&\lim_{x\to 2} \frac{x^4+3x^3-10x^2}{x^2-2x} \\
&= \lim_{x\to 2} \frac{x^2(x+5)(x-2)}{x(x-2)} \\
&= \lim_{x\to 2} x(x+5) \\
&= 14
\end{aligned}
$$

When encountering radicals, conjugates can be used.

$$
\begin{aligned}
&\lim_{x\to -4} \frac{x+4}{\sqrt{3x+13}-1} \\
&= \lim_{x\to -4} \frac{x+4}{\sqrt{3x+13}-1} \cdot \frac{\sqrt{3x+13}+1}{\sqrt{3x+13}+1} \\
&= \lim_{x\to -4} \frac{(\sqrt{3x+13}+1)(\sqrt{3x+13}+1)}{3x+13-1} \\
&= \lim_{x\to -4} \frac{(x+4)(\sqrt{3x+13}+1)}{3(x+4)} \\
&= \lim_{x\to -4} \frac{\sqrt{3x+13}+1}{3} \\
&= \frac{2}{3}
\end{aligned}
$$

When dealing with trigonometric equations, use trig identities (if direct substitution does not work).

$$
\begin{aligned}
&\lim_{x\to\frac{\pi}{2}} \frac{\cot^2(x)}{1-\sin(x)} \\
&= \lim_{x\to\frac{\pi}{2}} \frac{\cos^2(x)}{\left(\sin^2(x)\right)(1-\sin(x))} \\
&= \lim_{x\to\frac{\pi}{2}} \frac{1-\sin^2(x)}{\left(\sin^2(x)\right)(1-\sin(x))} \quad \text{(Pythagorean's Identity)} \\
&= \lim_{x\to\frac{\pi}{2}} \frac{(1+\sin(x))(1-\sin(x))}{(\sin(x))(1-\sin(x))} \\
&= \lim_{x\to\frac{\pi}{2}} \frac{1+\sin(x)}{\sin^2(x)}, \text{ for } x \neq (2k+1)\frac{\pi}{2} \\
&= 2
\end{aligned}
$$

However, functions can not always be factored, so in that case they will just be undefined.

$$
\begin{aligned}
&\lim_{x\to 1} \frac{2x}{x^2-7x+6} \\
&= \lim_{x\to 1} \frac{2x}{(x-6)(x-1)} \\
&= \frac{2}{0} \\
&= \text{undef}
\end{aligned}
$$

The different results achievable from direct substitution can mean different things. $\frac{k}{0}$ means that the limit does not exist, probably an asymptote. $\frac{0}{0}$ means that the limit is indeterminate, use manipulation and try again.

1.7 More Methods to Solve Limits (IB)

- **Conjugate the radical:**

If there is radical in a function, it can also be moved from the top to the denominator if direct substitution results in an indeterminate form. For example:

$$\begin{aligned}
\lim_{x\to 0}\frac{\sqrt{x+1}-1}{x} &= \lim_{x\to 0}\frac{\sqrt{x+1}-1}{x}\cdot\frac{\sqrt{x+1}+1}{\sqrt{x+1}+1} \\
&= \lim_{x\to 0}\frac{x+1-1}{x\left(\sqrt{x+1}+1\right)} \\
&= \lim_{x\to 0}\frac{1}{\sqrt{x+1}+1} \\
&= \frac{1}{2}
\end{aligned}$$

- **Changing the variables:**

  The original variable of the function can be substituted or mapped to another variable, and the limit can be solved with the new variable.

  Given:

$$\lim_{x\to 0}\frac{(x+1)^{\frac{1}{3}}-1}{x}$$

  Direct substitution results in indeterminate form. Therefore, we can substitute:

$$a = (x+1)^{\frac{1}{3}}$$

$$a^3 = x+1$$

$$x = a^3 - 1$$

$$\lim_{x\to 0} = \lim_{a^3\to 1} = \lim_{a\to 1}$$

  Put a back into the original function:

$$
\begin{aligned}
\lim_{x\to 0} \frac{(x+1)^{\frac{1}{3}} - 1}{x} &= \lim_{a\to 1} \frac{a-1}{a^3-1} \\
&= \lim_{a\to 1} \frac{a-1}{(a-1)(a^2+a+1)} \\
&= \lim_{a\to 1} \frac{1}{a^2+a+1} \\
&= \frac{1}{3}
\end{aligned}
$$

- **One-sided limits:**

  Sometimes the two different sided limits may not result in the same value. This method can be useful in dealing with absolute values.

$$
\lim_{x\to 10} \frac{|x-10|}{x-10}
$$

  Left-hand limit ($x < 10$):

$$
\lim_{x\to 10^-} \frac{-(x-10)}{x-10} = -1
$$

  Right-hand limit ($x > 10$):

$$
\lim_{x\to 10^+} \frac{x-10}{x-10} = 1
$$

  The left-hand and right-hand limits do not equate to the same value, therefore the overall limit does not exist.

$$
\lim_{x\to 10^-} f(x) \neq \lim_{x\to 10^+} f(x)
$$

1.8 Continuity

A function is continuous at a point if its right and left-hand side limits at that point are the same. In other words, it "can be drawn without lifting the pencil."

$$\lim_{x \to c^-} f(x) = \lim_{x \to c^+} f(x).$$

For a function to be *continuous for all real numbers*, it has to give a real number result for all real number x. Basically it's continuous over its **domain** (horizontal).

- $\sqrt{x+4}$ is continuous for all $x \geq -4$.
- $\sqrt[5]{x}$ is continuous for all $x \in \mathbb{R}$ (odd roots can handle negatives).
- $\ln x$ is continuous for all $x \geq 0$.
- $\frac{1}{x-3}$ is continuous for $x \neq 3$.

Removable discontinuity is a function, where the point of discontinuity can be "removed," and the graph of the new function would be almost identical to the original function.

Given:

$$\lim_{x \to c} f(x) = k < \infty,$$

where:

$$F(x) = \begin{cases} f(x) & \text{for } x \neq c \\ k & \text{for } x = c, \end{cases}$$

then $F(x)$ has removable discontinuity at k.

Jump discontinuity is when a part of a graph jumps from one y to another on the same x value. (See $f(x)$ in Figure 2.)

Infinite discontinuity usually occurs when there is a vertical asymptote, and the discontinuity occurs over the asymptote. Both sides of the asymptote approach that value, but never actually touch, so the function is not continuous.

1.9 Properties of a Function Using Limits (IB)

Limits can be used to find different properties of a function. Given the function:

$$f(x) = \frac{x^2 + 8x + 16}{x^2 + x - 12},$$

find the holes, x-intercept, y-intercept, vertical asymptote, horizontal asymptote, domain, range, and increasing/decreasing intervals.

- **Step 1: factor and simplify**

$$\begin{aligned} f(x) &= \frac{x^2 + 8x + 16}{x^2 + x - 12} \\ &= \frac{(x+4)^2}{(x+4)(x-3)} \\ &= \frac{x+4}{x-3}\ , x \neq -4, x \neq 3 \end{aligned}$$

- **Step 2: list the features of $f(x)$**
  - **Holes and discontinuity**

    $(x+4)$ was factored out from both the numerator and denominator, therefore there is a hole and the function is not continuous at $x = -4$.
  - **x-intercept**

$$f(x) = 0$$
$$\frac{x+4}{x-3} = 0$$
$$x = -4$$

However, there is a hole at $x = -4$, so there are no x-intercepts.

- **y-intercept**

$$f(0) = \frac{0+4}{0-3}$$
$$= -frac43$$

The y-intercept is at $y = -\frac{4}{3}$.

- **Vertical asymptote**

  The denominator is 0 when $x = 3$. Therefore, the vertical asymptote is at $x = 3$.

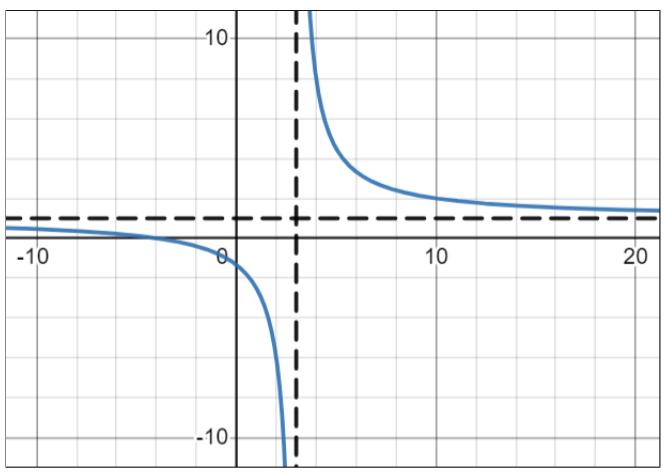

Figure 3: A graph of $f(x)$

- **Horizontal asymptote**

$$\lim_{x\to\infty} \frac{x+4}{x-3} = 1$$

  Therefore, the horizontal asymptote is at $y = 1$. The function approaches this line towards positive and negative infinity but never actually reaches it.

- **Domain**

$$\{x \in \mathbb{R} \mid x \neq -4, 3\}$$

  At $x = -4$ there is a hole, and at $x = 3$ there is a vertical asymptote.

- **Range**

$$\{y \in \mathbb{R} \mid y \neq 0, 1\}$$

At $y = 0$ there is a hole, and at $y = 1$ there is a horizontal asymptote.

- **Increasing intervals**

  N/A

- **Decreasing intervals**

$$x \in (-\infty, -4) \cup (-4, 3) \cup (3, \infty)$$

The graph decreases over all of x except for when there are holes or a vertical asymptote.

1.10 Squeeze Theorem

When it is hard to find the limit for a function, the squeeze theorem (AKA sandwich theorem) can be used. Basically find two other functions, one on top, and one below,

and use the limits of the two functions to "squeeze" the limit of the given function.

Given

$$f(x) \leq g(x) \leq h(x)$$

for all x in an open interval that includes c, and

$$\lim_{x \to c} f(x) = \lim_{x \to c} h(x) = L,$$

then,

$$\lim_{x \to c} g(x) = L.$$

Note that x and L can both be $\pm\infty$.

Example:

Problem:	$\lim_{x \to \infty} \frac{\sin x}{x}$
keep in mind that	$-1 \leq \sin x \leq 1$
divide by x	$\frac{-1}{x} \leq \frac{\sin x}{x} \leq \frac{1}{x}$
take limits of smaller functions	$\lim_{x \to \infty} \frac{-1}{x} = 0 = \lim_{x \to \infty} \frac{1}{x}$
Squeeze Theorem:	$\lim_{x \to \infty} \frac{\sin x}{x} = 0.$

The best way to solve the above problem is to first recognize the easier part of the problem, $\sin x$. Then manipulate the entire inequality so the middle function becomes the original problem. Solve limits of the two other functions to solve original limit.

Another example:

$$\lim_{x\to-\infty} \frac{x^2(\sin x + \cos^3 x)}{(x^2+1)(x-3)}$$

Note that:

$$-1 \leq \sin x \leq 1,$$

$$\because -1 \leq \cos x \leq 1$$

$$\therefore -1 \leq \cos^3 x \leq 1$$

$$-2 \leq \sin x + \cos^3 x \leq 2$$

x is approaching negative ∞, so $(x-3) < 0$

$$\frac{-2}{x-3} \geq \sin x + \cos^3 x \geq \frac{2}{x-3}$$

$$\frac{2x^2}{(x^2+1)(x-3)} \geq \sin x + \cos^3 x \geq \frac{-2x^2}{(x^2+1)(x-3)}$$

$$\lim_{x\to-\infty} \frac{2x^2}{(x^2+1)(x-3)} = 0$$

$$\lim_{x\to-\infty} \frac{-2x^2}{(x^2+1)(x-3)} = 0$$

$$\therefore \quad \lim_{x\to-\infty} \frac{x^2(\sin x + \cos^3 x)}{(x^2+1)(x-3)} = 0$$

1.

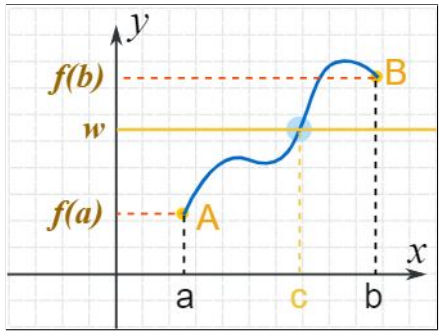

Figure 4: source

11 Intermediate Value Theorem

Given a **continuous** segment of a function $f(x)$, let $c \in [a, b]$ and w be in between $f(a)$ and $f(b)$. Then there must be **at least** on value c such that $f(c) = w$. In short, a continuous line from $a \to b$ must pass through every x and y value in between them. (Refer to Figure 3.) This goes both ways. If there is a c, then there is w. If there is a w, then there is c.

2 Differentiation: Definition and Fundamental

A derivative is the **instantaneous** rate of change of a function at a point. It's the average rate of change over an infinitely small interval. It has two main notations (names are not important here).

- **Lagrange's notation**: The derivative of $f(x)$ is $f'(x)$, pronounced "f prime". Higher order derivatives are written like $f''(x)$ or $f^2(x)$. In general it's written as $f^n(x)$, or with n ticks.
- **Leibniz's notation**: The derivative of f is $\frac{d}{dx}$, indicating a derivative with respect to x. When $y = f(x)$ the derivative can be written as $\frac{dy}{dx}$. Higher order derivatives are written like $\frac{d^n y}{dx^n}$.

2.1 Continuity and Differentiability

Differentiability: the function must be differentiable for every value in its domain.

Continuity: the function has no breaks over its domain, "can be drawn without lifting the pencil."

Differentiability *implies* continuity, but continuity does not mean differentiability.

2.2 Derivative as a Limit

Not the most useful, but might be on exam. College Board says: "You'll apply limits to define the derivative.

This is essentially the slope formula ($m = \frac{\Delta y}{\Delta x}$) as Δx becomes infinitely small.

$$\frac{d}{dx}f(x) = \lim_{h \to 0} \frac{f(x+h) - f(x)}{h}$$
$$\frac{d}{dx}f(a) = \lim_{x \to a} \frac{f(x) - f(a)}{x - a}$$

Example:

$$\text{Derivative of } \sin(x) \text{ at } x = 2$$
$$\lim_{h \to 0} \frac{f(2+h) - \sin(2)}{h}$$
$$\text{OR}$$
$$\lim_{x \to 2} \frac{\sin x - \sin(2)}{x - 2}$$

2.2.1 Secants and Tangents (IB)

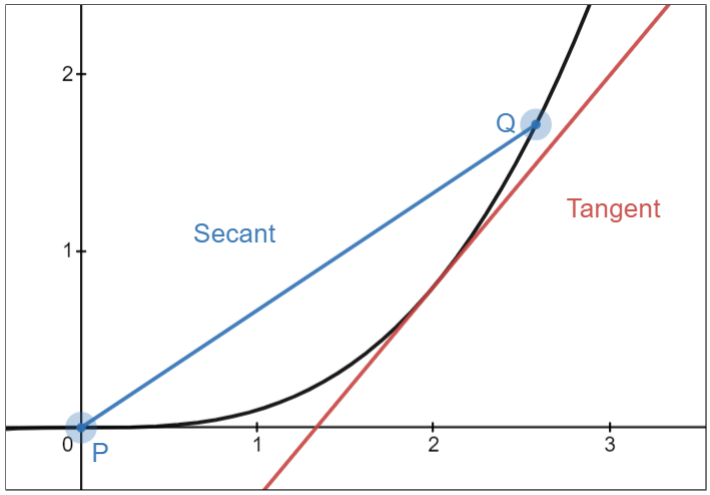

Figure 5: Tangent and secant of a curve

The **average rate of change** between two instances on a curve is represented by the slope of the secant.

As Q moves closer to P, the gradient of the secant PQ gets closer to the gradient of the tangent at P.

Example questions (solve using limits because IB):

1. Find the slope of the tangent to the parabola $y = x^2 - 1$ at the point $(2, 3)$.

   Let $f(x) = x^2 - 1$, therefore $a = 2$ and $f(a) = 3$.

$$\begin{aligned}
\text{Slope of tangent} &= \lim_{h \to 0} \frac{f(a+h) - f(a)}{h} \\
&= \lim_{h \to 0} \frac{((2+h)^2 - 1) - f(2)}{h} \\
&= \lim_{h \to 0} \frac{4 + 4h + h^2 - 1 - 3}{h} \\
&= \lim_{h \to 0} \frac{h^2 + 4h}{h} \\
&= \lim_{h \to 0} 4 + h \\
&= 4
\end{aligned}$$

Now that we know the slope $m = 4$ and one point $(2, 3)$, we can plug these into $y = mx + b$ to find the equation of the line. This is left as an exercise to the reader.

2. Find the points on the graph of $y = \frac{1}{x}$ where the gradient is $-\frac{1}{4}$.

   Let $f(a) = \frac{1}{a}$.

$$
\begin{aligned}
-\frac{1}{4} &= \lim_{h \to 0} \frac{f(a+h) - f(a)}{h} \\
&= \lim_{h \to 0} \frac{\frac{1}{a+h} - \frac{1}{a}}{h} \\
&= \lim_{h \to 0} \left(\frac{1}{h}\right) \left(\frac{1}{a+h} - \frac{1}{a}\right) \cdot \frac{a(a+h)}{a(a+h)} \\
&= \lim_{h \to 0} \left(\frac{1}{h}\right) \left(\frac{a - (a+h)}{a(a+h)}\right) \\
&= \lim_{h \to 0} \left(\frac{1}{h}\right) \left(\frac{-h}{a(a+h)}\right) \\
&= \lim_{h \to 0} \frac{-1}{a(a+h)} \\
-\frac{1}{4} &= -\frac{1}{a^2} \\
a &= \pm 2
\end{aligned}
$$

   Plugging $a = \pm 2$ back into $f(a)$ to get the points where the gradient is $-\frac{1}{4}$.

$$
\begin{aligned}
f(2) &= \frac{1}{2} \\
f(-2) &= -\frac{1}{2}
\end{aligned}
$$

   Therefore, the points at which the gradient of the slope is equal to $-\frac{1}{4}$ are:

$$\left(2, \frac{1}{2}\right), \left(-2, -\frac{1}{2}\right).$$

2.2.2 Normal Lines (IB)

The **normal line** at a point on a curve is the line perpendicular to the curve's tangent at that point. Therefore, the following equation is true (where m is slope):

$$m_{\text{normal}} \times m_{\text{tangent}} = -1.$$

Example: find the equation of the normal of the graph $y = \frac{1}{x+1}$ at $x = 3$.

Gradient of tangent (using limits because IB):

$$\begin{aligned}
\frac{dy}{dx} &= \lim_{h \to 0} \frac{\frac{1}{x+h+1} - \frac{1}{x+1}}{h} \\
&= \lim_{h \to 0} \frac{1}{h} \cdot \frac{x+1-(x+h+1)}{(x+h+1)(x+1)} \\
&= \lim_{h \to 0} \frac{1}{h} \cdot \frac{-h}{(x+h+1)(x+1)} \\
f'(x) &= \lim_{h \to 0} \frac{-1}{(x+1)^2} \\
f'(3) &= \frac{-1}{(3+1)^2} \\
&= \frac{-1}{16}
\end{aligned}$$

Gradient of the normal:

$$m_{\text{normal}} = \left(-\frac{1}{16}\right)^{-1} = -16.$$

Point where tangent meets curve:

$$f(3) = \frac{1}{4}$$

$$\text{point at } \left(3, \frac{1}{4}\right).$$

Given the slope ($m = -16$) and a point $\left(3, \frac{1}{4}\right)$ the equation of the normal can be derived. This is left as an exercise to the reader.

2.3 Differentiation Rules

2.3.1 Derivative of a constant

The derivative of a constant is always 0.

$$f(x) = C$$

$$f'(x) = C' = 0$$

2.3.2 Constants in a function

The constant can be moved outside the derivative.

$$(kf(x))' = kf'(x)$$

2.3.3 Sum rule

The derivative of the sum of many functions is the same as the sum of the derivatives of the individual functions. The same applies for subtraction.

$$[f_1(x) + f_2(x) + \cdots + f_n(x)]' = f_1'(x) + f_2'(x) + \cdots + f_n'(x).$$

2.3.4 Power Rule

Simply put the exponent at the front of the variable, then subtract 1 from the exponent. This also applies to negative or fractional exponents (radicals).

$$f(x) = x^p,\ p \in \mathbb{R}$$
$$f'(x) = px^{p-1}$$

2.3.5 Product Rule

$$[f(x) \cdot g(x)]' = f(x)g'(x) + f'(x)g(x)$$

2.3.6 Quotient Rule

Ho d-hi minus hi d-ho over hoho. (Hi is numerator and ho is denominator.)

$$\left(\frac{f(x)}{g(x)}\right)' = \frac{f'(x)g(x) - f(x)g'(x)}{g(x)^2}$$

2.3.7 Chain Rule

The chain rule allows for the differentiation of a *composition* of two or more function. Take the derivative of the inner function, the multiply that by the derivative of the outer function.

$$\frac{d}{dx}\left[f\left(g(x)\right)\right] = f'\left(g(x)\right)g'(x).$$

Example, derivative of $\sin x^2$:

$$f(x) = \sin x$$
$$g(x) = x^2$$
$$\frac{d}{dx}\left[f\left(g(x)\right)\right] = f'\left(g(x)\right)g'(x)$$
$$\frac{d}{dx}\left(\sin x^2\right) = \cos x^2\ 2x$$

2.4 Exponential Functions

Can be solved like the **chain rule**, with the base and exponent as the outer and inner functions, respectively. The generalized formula is:

$$\frac{d}{dx}\left(a^x\right) = a^x \ln a.$$

The only exception is in e^x.

$$\frac{d}{dx}\left(e^x\right) = e^x.$$

2.5 Logarithmic Functions

The derivative of $\ln x$ is:

$$\frac{d}{dx}\left(\ln x\right) = \frac{1}{x}.$$

This can be used to derive the derivative of other base log functions:

$$\begin{aligned}
\frac{d}{dx}\left(\log_a x\right) &= \frac{d}{dx}\left(\frac{\ln x}{\ln a}\right) \\
&= \frac{a}{\ln a} \cdot \frac{d}{dx}\left(\ln x\right) \\
&= \frac{1}{\ln a} \cdot \frac{1}{x} \\
\frac{d}{dx}\left(\log_a x\right) &= \frac{1}{x \ln a}
\end{aligned}$$

2.6 Trigonometric Functions

There really isn't an easy way to memorize these, just try finding patterns. If you do enough problems you'll get to know them better.

Do note that all of the functions other than sin nas cos can be derived using the quotient or chain rules.

$f(x)$	$\frac{dy}{dx}$
$\sin x$	$\cos x$
$\cos x$	$-\sin x$
$\tan x$	$\frac{1}{\cos^2 x}$
$\cot x$	$-\frac{1}{\sin^2 x}$
$\sec x$	$\tan x \sec x$
$\csc x$	$-\cot x \csc x$

3 Differentiation: Composite, Implicit, and Inverse Functions

---

3.1 Implicit Differentiation

Implicit differentiation is taking the derivative of both sides of an equation with respect to two variables, usually x and y, by treating one variable as a function of the other. (Usually y is a function of x.)

Example:

$$
\begin{aligned}
x^2 + y^2 &= 1 \\
\frac{d}{dx}\left(x^2 + y^2\right) &= \frac{d}{dx} \\
\frac{d}{dx}\left(x^2\right) + \frac{d}{dx}\left(y^2\right) &= 0 \\
2x + 2y \cdot \frac{dy}{dx} &= 0 \\
x + y \cdot \frac{dy}{dx} &= 0 \\
\frac{dy}{dx} &= -\frac{x}{y}
\end{aligned}
$$

When taking the derivative of y^2, multiply by $\frac{dy}{dx}$ because the equation is being taken **as a function of** x.

3.2 Inverse Functions

The following formula can be derived using the chain rule:

$$
\begin{aligned}
g(x) &= f^{-1}(x) \\
g'(x) &= \frac{1}{f'\left(g(x)\right)}.
\end{aligned}
$$

Example, find $(f^{-1})'(1)$:

$$
\begin{aligned}
f(x) = e^x \Rightarrow f^{-1}(x) &= \ln x \\
f'(x) &= e^x \\
(f^{-1})'(x) &= \frac{1}{f'\left(f^{-1}(x)\right)} \\
&= \frac{1}{f'(\ln x)} \\
&= \frac{1}{f'(\ln(1))} \\
&= \frac{1}{e^{\ln(1)}} \\
&= \frac{1}{1} \\
(f^{-1})'(x) &= 1
\end{aligned}
$$

3.3 Inverse Trigonometric Functions

These equations can be found using implicit differentiation along with trig identities. *An in depth explanation for each is under the table.*

$f(x)$	$\frac{d}{dx}$
$\arcsin(x)$	$\frac{1}{\sqrt{1-x^2}}$
$\arccos(x)$	$-\frac{1}{\sqrt{1-x^2}}$
$\arctan(x)$	$\frac{1}{1+x^2}$

For the following explanations, keep in mind the Pythagorean Identity, $\sin^2 x + \cos^2 x = 1$.

- $\arcsin x$

$$
\begin{aligned}
y = \arcsin x \;\Rightarrow\; x &= \sin y \\
\frac{d}{dx}(\sin y) &= \frac{d}{dx}(x) \\
(\cos y)\frac{dy}{dx} &= 1 \\
\frac{dy}{dx} &= \frac{1}{\cos y} \\
&= \frac{1}{\sqrt{1-\sin^2 y}} \quad * \\
\frac{dy}{dx} &= \frac{1}{\sqrt{1-x^2}}
\end{aligned}
$$

- $\arccos x$

$$
\begin{aligned}
y = \arccos x \;\Rightarrow\; x &= \cos y \\
\frac{d}{dx}(\cos y) &= \frac{d}{dx}(x) \\
(-\sin y)\frac{dy}{dx} &= 1 \\
\frac{dy}{dx} &= -\frac{1}{\sin y} \\
&= -\frac{1}{\sqrt{1-\cos^2 y}} \quad * \\
\frac{dy}{dx} &= -\frac{1}{\sqrt{1-x^2}}
\end{aligned}
$$

- $\arctan x$

$$
\begin{aligned}
y = \arctan x \;\Rightarrow\; x &= \tan y \\
\frac{d}{dx}(\tan y) &= \frac{d}{dx}(x) \\
\frac{1}{cos^2 y} \cdot \frac{dy}{dx} &= 1 \\
\frac{dy}{dx} &= \cos^2 y \\
&= \frac{\cos^2 y}{\cos^2 y + \sin^2 y} \quad *^1 \\
&= \frac{1}{1 + \frac{\sin^2 y}{\cos^2 y}} \quad *^2 \\
&= \frac{1}{1 + \tan^2 y} \\
\frac{dy}{dx} &= \frac{1}{1 + x^2}
\end{aligned}
$$

$*^2$ Divide top and bottom by $\frac{1}{\cos^2 y}$.

3.4 Higher Order Derivatives

To find higher order derivatives, simply take the derivative of the previous order derivative (also applies to implicit differentiation):

$$\frac{d^n y}{dx^n} f(x) = \frac{dy}{dx}\left(\frac{d^{n-1} y}{dx^{n-1}} f(x)\right).$$

Example, find second derivative of $2\cos\left(\frac{x}{2}\right)$:

$$
\begin{aligned}
f(x) &= 2\cos\left(\frac{x}{2}\right) \\
f'(x) &= -\sin\left(\frac{x}{2}\right) \\
f''(x) &= -\frac{\cos\left(\frac{x}{2}\right)}{2}
\end{aligned}
$$

4 Contextual Applications of Differentiation

4.1 Straight-line motion: position, velocity, and acceleration

Position is where something is at a specific time ($x(t)$).

Velocity is how fast something is moving at a specific time ($v(t)$). It determines which direction the object is headed.

$$v(t) \begin{cases} < 0 \;\Rightarrow\; \text{Left} \\ = 0 \;\Rightarrow\; \text{Neither} \\ > 0 \;\Rightarrow\; \text{Right} \end{cases}$$

Acceleration determines whether the velocity is increasing or decreasing at a specific time. If its sign is the same as the sign of velocity, the object is speeding up. If the two signs are different, the object is slowing down. If acceleration is 0, the object maintains the same velocity.

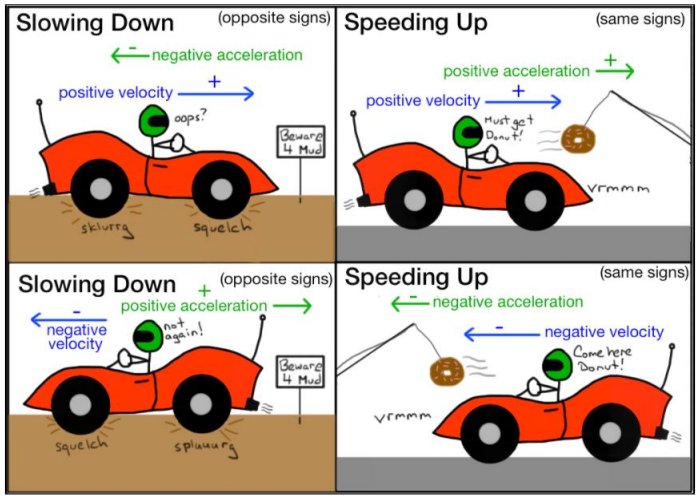

Figure 6: source

* * * * *

The cartoon down below explains this relationship quite well.

Position, velocity, and acceleration are related in the following way:

$$x'(t) = v(t)$$
$$v'(t) = a(t).$$

4.2 Related Rates

In simple terms, related rates is using implicit differentiation and given variables to solve for unknown variables.

Examples:

1. Given the equation: $\frac{x}{y} = 9$ and, $\frac{dy}{dt} = -\frac{2}{3}$, **find** $\frac{dx}{dt}$ **when** $x = 3$.

   Solution:

First differentiate $\frac{x}{y} = 9$ with respect to t.

$$\frac{x}{y} = 9$$

$$\frac{y \cdot \frac{dx}{dt} - x \cdot \frac{dy}{dt}}{y^2} = 0$$

To solve for $\frac{dx}{dt}$, we first have to solve for y.

$$\frac{x}{y} = 9$$

$$\frac{3}{y} = 9$$

$$y = \frac{1}{3}$$

Finally, plugging in all the variables.

$$\frac{y \cdot \frac{dx}{dt} - x \cdot \frac{dy}{dt}}{y^2} = 0$$

$$\frac{\frac{1}{3} \cdot \frac{dx}{dt} - 3 \cdot -\frac{2}{3}}{\left(\frac{1}{3}\right)^2} = 0$$

$$\frac{\frac{dx}{dt}}{3} + 2 = 0$$

$$\frac{\frac{dx}{dt}}{3} = -2$$

$$\frac{dx}{dt} = -6$$

2. The surface area of a sphere is increasing at a rate of 14π square meters per hour. At a certain instant, the surface area is 26π square meters. **What is the rate of change of the volume of the sphere at that instant (in cubic meters per hour)?** (Question from Khan Academy.)

   Solution:

The surface area (SA) of a sphere with radius r is $4\pi r^2$.

The volume (V) of a sphere with radius r is $\frac{4}{3}\pi r^3$.

First identify what is given:

- $SA = 36\pi$
- $\frac{dSA}{dt} = 14\pi$

Next, what is unknown:

- r, the radius of the sphere.
- $\frac{dr}{dt}$, the rate of change of the radius at the instant specified.
- V, the volume of the sphere (it will be seen later that this is actually not needed, 36π if you're curious).
- $\frac{dV}{dt}$, the rate of change of the volume at the instant specified (what the question is asking for).

Solving for r:

$$SA = 4\pi r^2$$
$$36\pi = 4\pi r^2$$
$$9 = r^2$$
$$r = 3$$

Next, take the derivative of $SA = 4\pi r^2$ with respect to time, t, to solve for the rate of change of r at the instant.

$$SA = 4\pi r^2$$
$$\frac{dSA}{dt} = 8\pi r\frac{dr}{dt}$$
$$14\pi = 24\pi\frac{dr}{dt}$$
$$\frac{dr}{dt} = \frac{7}{12}$$

Finally, take the derivative of $V = \frac{4}{3}\pi r^3$ with respect to time, t, to solve for the rate of change of volume.

$$\begin{aligned} V &= \frac{4}{3}\pi r^3 \\ \frac{dV}{dt} &= \frac{4}{3}\pi 3r^2 \frac{dr}{dt} \\ &= 4\pi r^2 \frac{dr}{dt} \quad * \\ &= 4\pi 3^2 \cdot \frac{7}{12} \\ \frac{dV}{dt} &= 21\pi \end{aligned}$$

*Note that $4\pi r^2$ also happens to be the surface area of the sphere.

4.3 Local Linearity and Approximation

Local linearity is the understanding that if we zoom in really, really close to a point on a graph that is differentiable on all points in its domain, it would eventually be a straight line, *the tangent line*.

The general formula for the equation of the tangent line of function u at $x = a$ is:

$$y = u'(a)(x - a) + u(a).$$

This can be useful in approximating values on a graph that are close to another, known value. For example, in Figure 5, point A is at $\sqrt{0.25} = 0.5$. Point B is at $\sqrt{0.3}$, which is a bit harder to calculate. But it can be observed that the tangent line at $x = 0.25$ comes really close in y value to point B. If the equation of the tangent line was calculated, we could approximate point B.

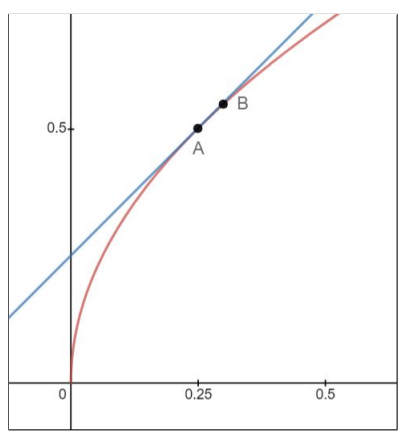

Figure 7: the red (curved) line is $\sqrt{x}$, with its blue tangent line at $x = 0.25$.

Approximating point B in Figure 5:

Point A is at $(0.25, 0.5)$. The slope of the tangent line can be found using differentiation.

$$\begin{aligned} f(x) &= \sqrt{x} \\ &= x^{\frac{1}{2}} \\ f'(x) &= \frac{1}{2\sqrt{x}} \end{aligned}$$

Plugging in all of this into the line equation:

$$\begin{aligned} y &= f'(0.25)(x - 0.25) + f(0.25) \\ &= 1(x - 0.25) + 0.5 \\ y &= x + 0.25 \end{aligned}$$

Now plugging in the x value of point B, which is 0.3:

$$\begin{aligned} y &= 0.3 + 0.25 \\ y &= 0.55 \end{aligned}$$

The approximation for point B is $(0.3, 0.55)$. Using a calculator, the real value of B is $(0.3, 0.5477)$, which is really close.

Another example of this, in a more similar formatting to what would be on an AP exam:

Let g be a differentiable function with $g(4) = 6$ and $g'(4) = -2$. **What is the value of the approximation of $g(4.2)$ using the function's local linear approximation at $x = 4$?**

Plug all of the given information into the line equation formula.

$$\begin{aligned} y &= g'(4)(x-4) + g(4) \\ &= -2(x-4) + 6 \\ &= -2x + 8 + 6 \\ y &= -2x + 14 \end{aligned}$$

Now solve with $x = 4.2$:

$$\begin{aligned} y &= -2 \cdot 4.2 + 14 \\ &= -8.4 + 14 \\ y &= 5.6 \end{aligned}$$

4.4 L'Hôpital's Rule

L'Hôpital's Rule states the following:

IF

$$\lim_{x \to c} \frac{f(x)}{g(x)} = \frac{0}{0} \quad \text{OR} \quad \lim_{x \to c} \frac{f(x)}{g(x)} = \frac{\pm\infty}{\pm\infty}$$

THEN

$$\lim_{x \to c} \frac{f(x)}{g(x)} = \lim_{x \to c} \frac{f'(x)}{g'(x)}$$

Examples:

1. Indeterminate form $\frac{0}{0}$:

$$\lim_{x\to 0} \frac{\sin x}{x} = \frac{0}{0}$$

Take the derivative of the top and bottom (separately).

According to L'Hopital's rule:

$$\lim_{x\to 0} \frac{\sin x}{x} = \lim_{x\to 0} \frac{\cos x}{1}$$

$$= \frac{1}{1}$$

$$= 1$$

2. Indeterminate form $\frac{\infty}{\infty}$: $\lim_{x\to\infty} \frac{e^x}{x^2}$

$$\lim_{x\to\infty} \frac{e^x}{x^2} = \frac{\infty}{\infty}$$

Take the derivative of the top and bottom (separately).

According to L'Hopital's rule:

$$\lim_{x\to\infty} \frac{e^x}{x^2} = \lim_{x\to\infty} \frac{e^x}{2x}$$

$$\lim_{x\to\infty} \frac{e^x}{2x} = \frac{\infty}{\infty}$$

Apply L'Hopital's rule again:

$$\lim_{x\to\infty} \frac{e^x}{2x} = \lim_{x\to\infty} \frac{e^x}{2}$$

$$= \frac{\infty}{2}$$

$$= \infty$$

5 Analytical Applications of Differentiation

5.1 Mean Value Theorem

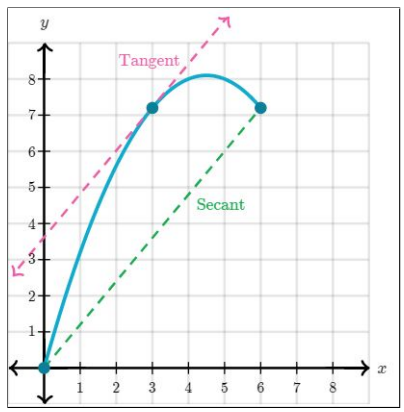

Figure 8: source

The mean value theorem states that for any arc between two endpoints on a graph, there will be a point whose tangent line will be parallel to the secant line between the two endpoints.

More precisely, given a **continuous and differentiable** function f, in the interval $[a, b]$, there exists a number c such that $f'(c)$ is equal to the average rate of change over $[a, b]$.

$$f'(c) = \frac{f(b) - f(a)}{b - a}$$

See Figure 6.

5.2 Extreme Value Theorem

If $f(x)$ is a continuous function over the closed interval $[a, b]$, then there exists a maximum and minimum value of $f(x)$. More formally, there must exist numbers c and d in $[a, b]$ such that:

$$f(c) \leq f(x) \leq f(d) \quad \forall x \in [a, b]$$

($\forall$ means for all.)

5.3 First Derivative Test, Second Derivative Test, and Candidates Test

The first derivative test, second derivative test, and candidates test are used together to find relative (local) and absolute (global) extremum in a function.

5.3.1 Relative (Local) Extrema

A **relative maximum** is a point where the value of the function is largest. The direction changes from increasing to decreasing (highest point).

Similarly, a **relative minimum** is a point where the value of the function is smallest. The direction changes from decreasing to increasing (lowest point).

Using the first derivative test:

Critical points are points where the derivative of the function is 0 or undefined. At critical points, there is either an extrema or a point of inflection. For now, we are only concerned with extrema.

Example: finding the relative extremum of $f(x) = \frac{x^2}{x-1}$.

$$f(x) = \frac{x^2}{x-1}$$

$$f'(x) = \frac{x^2 - 2x}{(x-1)^2}$$

Find the points where $f'(x)$ is 0 or undefined:

x	$f'(x)$
$0, 2$	0
1	undef

Next, test the intervals between the critical points to see whether the function is increasing or decreasing. Simply pick a random number in the interval and see if the derivative is positive or negative at that number.

Interval	$f'(x)$	Slope of $f(x)$
$(-\infty, 0)$	$+$	$\nearrow$
$(0, 1)$	$-$	$\searrow$
$(1, 2)$	$-$	$\searrow$
$(2, \infty)$	$+$	$\nearrow$

At $x = 0$, $f'(x)$ switches from positive to negative, so $f(x)$ has a relative maximum. Similarly, at $x = 2$, $f'(x)$ switches from negative to positive, so $f(x)$ has a relative minimum.

Using the second derivative test:

The second derivative test can make it a lot easier to determine if a critical point is a maximum or minimum.

Given

$$f'(x) = 0,$$

then:

$$f''(x) \begin{cases} > 0 \;\Rightarrow\; \text{Minimum point at } x \\ < 0 \;\Rightarrow\; \text{Maximum point at } x \\ = 0 \;\Rightarrow\; \text{Test is inconclusive} \end{cases}$$

One way to remember this is that when f reaches a maximum point, its slope gradually decreases, before reaching 0 then becoming negative. The slope of the first derivative is the second derivative, so if $f'(x)$ is decreasing, $f''(x)$ is negative. Vice versa for a minimum point.

5.3.2 Absolute (Global) Extrema

An absolute extrema is a point on a function where it achieves its greatest or least possible value. Finding the absolute extrema is very similar to finding the relative extrema. The only extra thing to consider are the endpoints of the given interval. (Interval can be entire domain.)

Example (closed domain):

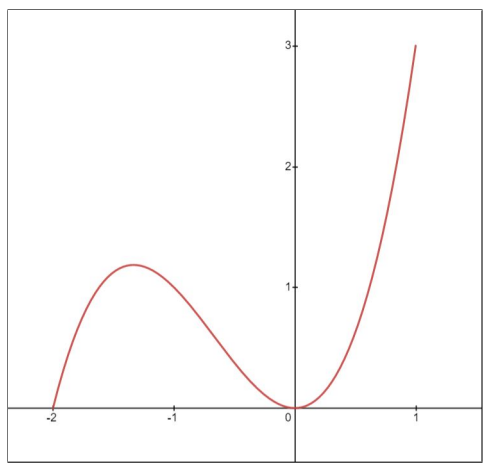

Figure 9: $f(x) = x^3 + 2x^2$ $\{-2 \leq x \leq 1\}$

Find the global extrema of $f(x) = x^3 + 2x^2$ over the interval $-2 \leq x \leq 1$ (Figure 7).

Using the first derivative test to find critical points:

$$f(x) = x^3 + 2x^2$$
$$f'(x) = 3x^2 + 4x$$

Find the points where $f'(x)$ is 0 or undefined:

x	$f'(x)$
$-\frac{4}{3}, 0$	0

Next, test the intervals between the endpoints and critical points to see whether they are increasing or decreasing.

Interval	$f'(x)$	Slope of $f(x)$
$(-2, -\frac{4}{3})$	$+$	$\nearrow$
$(-\frac{4}{3}, 0)$	$-$	$\searrow$
$(0, 1)$	$+$	$\nearrow$

Over the closed interval, $(-2, 0)$ and $(0, 0)$ are the relative minimums and $(-\frac{4}{3}, 1.185)$ and $(1, 3)$ are the relative maximums.

Both $(-2, 0)$ and $(0, 0)$ have the same y value, so they are both absolute minimums. $(1, 3)$ has the greatest y value so it's the absolute maximum.

5.3.3 Concavity and Points of Inflection

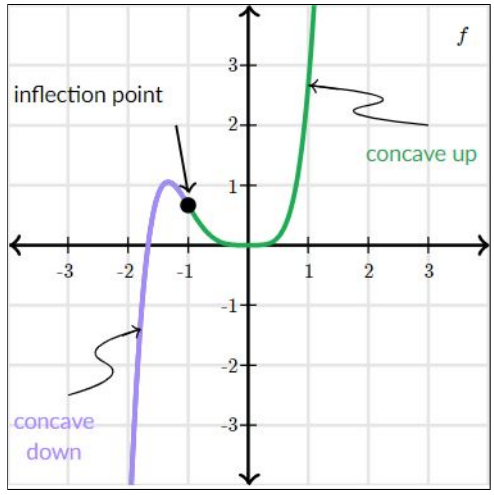

Figure 10: source

Concavity is the sign of curvature of a function. Parts of a graph can either be *concave up* or *concave down*. When the concavity is concave up, the first derivative is increasing, thus the second derivative is positive. When the concavity is concave down, the first derivative is decreasing, thus the second derivative is negative.

Inflection points are where the concavity flips. At inflection points both the first

and second derivatives are 0.

Note: when checking if a candidate is an inflection point, the second derivative must change signs!

5.4 Sketching Graphs and Derivatives of Functions

Find maximums, minimums, and points of inflection using first and second derivative tests. It may also be useful to find the zeroes of the function. Then just connect the dots to make the graph.

5.5 Solving Optimization Problems

Optimization problems involve finding the largest or smallest something can be. This can be done by first finding a $f(x)$ to represent the relationship, then using $f'(x)$ to find the maximum or minimum.

Examples:

1. Find the x value for which $y = 2x + 3$ is the closest to the origin.

   Solution:

   Distance from (x, y) to the origin is:

$$D = \sqrt{x^2 + y^2}.$$

   Plug in the given equation:

$$\begin{aligned} D &= \sqrt{x^2 + y^2} \\ D(x) &= \sqrt{x^2 + (2x+3)^2} \\ &= \sqrt{5x^2 + 12x + 9}. \end{aligned}$$

   Next, take the derivative of $D(x)$ to find its minimum. It may actually be hard to solve for the 0s or undefined values of $D'(x)$, so let $L(x) = (D(x))^2$. These two functions will have their minimum values at the same x, so just take the derivative of $L(x)$ instead.

$$\begin{aligned} L(x) &= 5x^2 + 12x + 9 \\ L'(x) &= 10x + 12 \end{aligned}$$

   Find its critical points where it is 0 or undefined.

$$\begin{aligned} L'(x) &= 0 \\ 10x + 12 &= 0 \\ x &= -\frac{6}{5} \end{aligned}$$

   Use the second derivative test to see if $x = -\frac{6}{5}$ is actually a minimum value.

$$\begin{aligned} L'(x) &= 10x + 12 \\ L''(x) &= 10 \end{aligned}$$

   Because $L''(x)$ is always positive for all x, it can be concluded that $x = -\frac{6}{5}$ is indeed a minimum point, and the final answer.

* * * * *

2. Find the maximum product of two positive numbers whose sum is 300.

   Solution:

   The question asks to maximize xy given $x+y=300$. The first step is to represent this in a function in terms of x, $f(x)$.

$$\begin{aligned} x+y &= 300 \\ y &= 300-x \\ xy &= x(300-x) \\ f(x) &= x(300-x) \\ &= 300x - x^2 \end{aligned}$$

   Following the same steps as the previous example to find the maximum of $f(x)$:

$$\begin{aligned} f(x) &= 300x - x^2 \\ f'(x) &= 300 - 2x. \end{aligned}$$

   Find critical points:

$$\begin{aligned} f'(x) &= 0 \quad \text{(or undefined)} \\ 300 - 2x &= 0 \\ x &= 150. \end{aligned}$$

   Second derivative test:

$$\begin{aligned} f'(x) &= 300 - 2x \\ f''(x) &= -2 \\ f''(x) &< 0 \quad \forall\, x \in \mathbb{R} \end{aligned}$$

Therefore, the x value that yields the maximum product is 150. Now to find y:

$$\begin{aligned} x + y &= 300 \\ 150 + y &= 300 \\ y &= 150 \end{aligned}$$

$$\therefore x = 150,\ y = 150.$$

$$* * * * *$$

3. We want to construct a cylindrical can with a bottom but no top that will have a volume of 30 cm^3. Determine the dimensions of the can that will minimize the amount of material needed to construct the can.

   Solution:

$$\begin{aligned} V &= \pi r^2 h \\ SA &= \pi r^2 + 2\pi r h \end{aligned}$$

   Solve for h to minimize r:

$$\begin{aligned} \pi r^2 h &= 30 \\ h &= \frac{30}{\pi r^2}. \end{aligned}$$

   Plug this into the SA equation:

$$\begin{aligned} SA(r) &= \pi r^2 + 2\pi r \left(\frac{30}{\pi r^2}\right) \\ &= \pi r^2 + \frac{60}{r} \end{aligned}$$

Take derivative and find the critical points:

$$SA'(r) = 2\pi r - \frac{60}{r^2}.$$

Critical points at:

$$r = 0,\ \sqrt[3]{\frac{30}{\pi}}$$

*Note that $r = 0$ does not exist, as the radius can not be 0.

Second derivative test:

$$SA''(r) = 2\pi + \frac{120}{r^3}$$

$$SA''\left(\sqrt[3]{\frac{30}{\pi}}\right) > 0$$

$$\therefore \sqrt[3]{\frac{30}{\pi}} \text{ is the minimum } r.$$

Plug r into $h = \frac{30}{\pi r^2}$.

Final answer:

$$r = \sqrt[3]{\frac{30}{\pi}}$$

$$h \approx 2.1215.$$

5.6 Behaviors of Implicit Relations

Implicit relations can be useful in solving for unknown values or line equations. The key takeaway is that the variables used in the original function can be substituted back and forth with its higher order derivatives.

Examples:

1. Consider the curve given by $x^3 + xy = -2$. It can be shown that $\frac{dy}{dx} = \frac{-3x^2-y}{x}$.

Find the point where the tangent line of the curve is horizontal.

Solution:

For the tangent line to be horizontal, the slope has to be 0. This means that the numerator of $\frac{dy}{dx}$ must be 0, but the denominator can not be 0. Simply solve the system of equations:

$$\begin{cases} x^3 + xy = -2 \\ -3x^2 - y = 0 \\ x \neq 0. \end{cases}$$

$$\begin{aligned} -3x^2 - y &= 0 \\ y &= -3x^2 \end{aligned}$$

$$\begin{aligned} x^3 + x(-3x^2) &= -2 \\ x^3 - 3x^3 &= -2 \\ -2x^3 &= -2 \\ x &= 1 \end{aligned}$$

$$\begin{aligned} y &= -3(1)^2 \\ &= -3 \end{aligned}$$

Therefore, at $(1, -3)$, the slope of the tangent line is 0, and thus it is horizontal.

6 Integration and Accumulation of Change

The accumulation of change is the net change of a quantity. This is not the same thing as simply the quantity. The accumulation of change takes into consideration

time, and it is the quantity over a specified time period. There may be some quantity before or after this time period, but we would not count that.

6.1 Riemann Sums

A Riemann Sum can be used to approximate the area under a curve. It splits up the area into several rectangles, where the height matches up with the function. The sum of the areas of the rectangles provides a somewhat decent approximation of the actual area.

6.1.1 Types of Riemann Sums

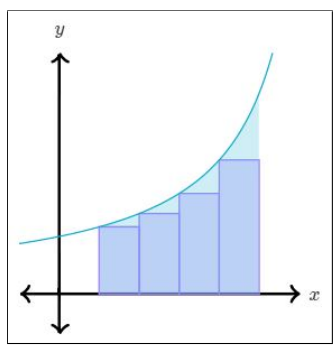

Figure 11: left Riemann sums, source

- **Left Riemann Sums** line up the left side of the rectangle with the curve of the function.

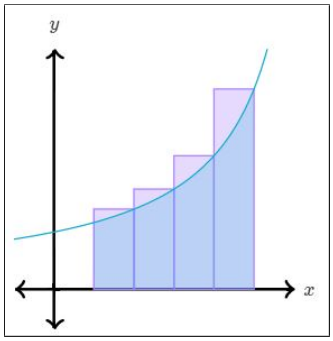

Figure 12: right Riemann sums, source

- **Right Riemann Sums** line up the right side of the rectangle with the curve of the function.

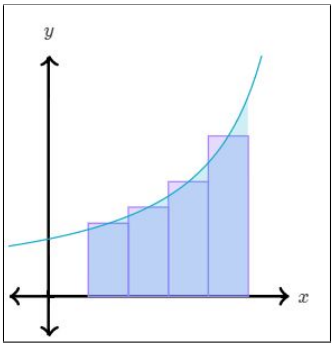

Figure 13: midpoint Riemann sums, source

- **Midpoint Riemann Sums** line up the middle of the rectangle with the curve of the function.

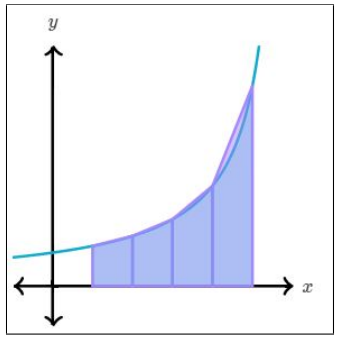

Figure 14: trapezoidal sums, source

- There is another way to approximate areas under a curve, called a **trapezoidal sum**. Trapezoids are used, and its two bases touch the curve of the function.

With each type of sum, the more shapes that we have, the closer the approximation would be to the actual area. This can be achieved by making Δx, the base of the rectangle, smaller and smaller.

6.1.2 Riemann Sums in Summation Notation

Given a Riemann sum over the interval $[a, b]$ with n rectangles of equal width, we can define $\Delta x = \frac{b-a}{n}$. The bottom right corner of each rectangle will be x_i, so $x_i = a + \Delta x \cdot i$.

Left	Right
$\sum_{i=0}^{n-1} \Delta x \cdot f(x_i)$	$\sum_{i=1}^{n} \Delta x \cdot f(x_i)$

6.2 Definite Integrals

As Δx gets smaller and smaller in Riemann Sums, we are able to get better and better approximations of the area under a curve. However, it is impossible to calculate the exact area under the curve using a finite number of rectangles. In order to do so,

we need an infinitely small Δx, or a limit that approaches 0. Definite integrals can find the *exact* area of an interval under a curve.

The definite integral notation over the interval $[a, b]$ of $f(x)$ is:

$$\int_a^b f(x)\,dx.$$

The connection between a definite integral and Riemann sum is as follows:

$$\int_a^b f(x)\,dx = \lim_{n\to\infty} \sum_{i=1}^{n} \Delta x \cdot f(x_i)$$

where $\Delta x = \frac{b-a}{n}$ and $x_i = a + \Delta x \cdot i$.

* * * * *

Example of writing definite integral as Riemann sum:

$$\int_\pi^{2\pi} \sin(x)\,dx$$

First find Δx:

$$\begin{aligned}\Delta x &= \frac{b-a}{n} \\ &= \frac{2\pi - \pi}{n} \\ &= \frac{\pi}{n}.\end{aligned}$$

Next, find x_i:

$$\begin{aligned}x_i &= a + \Delta x \cdot i \\ &= \pi + \frac{\pi}{n} \cdot i \\ &= \pi + \frac{\pi i}{n}.\end{aligned}$$

Putting everything together:

$$\int_a^b f(x)\,dx = \lim_{n\to\infty} \sum_{i=1}^{n} \Delta x \cdot f(x_i)$$

$$\int_\pi^{2\pi} \sin(x)\,dx = \lim_{n\to\infty} \sum_{i=1}^{n} \frac{\pi}{n} \cdot \cos\left(\pi + \frac{\pi i}{n}\right).$$

6.3 The Fundamental Theorem of Calculus

The fundamental theorem of calculus goes as follows:

Let f be a function that is continuous over the interval $[a, b]$, and let:

$$F(x) = \int_a^x f(t)\,dt.$$

F is the antiderivative of f, or in other words, the derivative of F is f. This can then tell us how to solve for the area under a curve using antidifferentiation.

$$\int_a^b f(x)\,dx = F(b) - F(a)$$

6.4 Antiderivatives and Integration Techniques

Antiderivatives are how to get from $f'(x)$ back to $f(x)$. With any antiderivative rule, it can be differentiated and be back to its original function. The antiderivative symbol is just the interval symbol without the defined interval. (Also known as indefinite integrals.)

It is important that we must add a constant (usually represented by C), to the end of all antiderivatives. This is because the derivative of *any* constant is 0. By adding a constant we can consider all possible antiderivatives.

6.4.1 Reverse Power Rule

$$\int x^n \, dx = \frac{x^{n+1}}{n+1} + C$$

$$\begin{aligned}\int \sqrt[m]{x^n} \, dx &= \int x^{\frac{n}{m}} \, dx \\ &= \frac{x^{\frac{n}{m}+1}}{\frac{n}{m}+1} + C\end{aligned}$$

This would also apply to the antiderivative of a constant.

$$\begin{aligned}\int A \, dx &= \int Ax^0 \, dx \\ &= \frac{Ax^1}{1} + C \\ &= Ax + C\end{aligned}$$

6.4.2 Reverse Power Rule Exception

$$\int \frac{1}{x} \, dx = \ln|x| + C$$

6.4.3 Exponential Functions

$$\int e^x \, dx = e^x + C$$

$$\int a^x \, dx = \frac{a^x}{\ln(a)} + C$$

6.4.4 Trigonometric Functions

$$\int \sin(x)\,dx = -\cos(x) + C$$

$$\int \cos(x)\,dx = \sin(x) + C$$

$$\int \sec^2(x)\,dx = \tan(x) + C$$

$$\int \csc^2(x)\,dx = -\cot(x) + C$$

$$\int \sec(x)\tan(x)\,dx = \sec(x) + C$$

$$\int \csc(x)\cot(x)\,dx = -\csc(x) + C$$

6.4.5 Special Case Trigonometric Functions

These integrals may look messy, but they actually are quite common on AP exams. It's useful to recognize these patterns to avoid unnecessary and tedious extra work.

$$\int \frac{1}{\sqrt{a^2 - x^2}}\,dx = \arcsin\left(\frac{x}{a}\right) + C$$

$$\int \frac{1}{a^2 + x^2}\,dx = \frac{1}{a}\arctan\left(\frac{x}{a}\right) + C$$

6.4.6 Integration by Parts (Products)

Integration by parts can be used to find the antiderivative of the product of functions. It can also be referred to as the reverse product rule, as it can be derived by rearranging the product rule.

$$\int f(x)g'(x)\,dx = f(x)g(x) - \int f'(x)g(x)\,dx$$

For integration by parts to be the most useful, $f(x)$ should be a function that is easy to take the derivative of, and $g(x)$ should be a function that is easy to take the antiderivative of.

For example, find the indefinite integral

$$\int x\cos(x)\,dx.$$

Let $f(x) = x$ and $g'(x) = \cos(x)$. Next, plug everything in to the equation and solve:

$$\begin{aligned}\int x\cos(x)\,dx &= x\sin(x) - \int 1\cdot\sin(x)\,dx \\ &= x\sin(x) - (-\cos(x)) + C \\ &= x\sin(x) + \cos(x) + C.\end{aligned}$$

Another example of this method, find the indefinite integral

$$\int \ln(x)\,dx.$$

Let $f(x) = \ln(x)$ and $g'(x) = 1$. Therefore, $f'(x) = \frac{1}{x}$ and $g(x) = x$. Plug everything into the equation and solve:

$$\begin{aligned}\int \ln(x)\,dx &= \int \ln(x)\cdot 1\,dx \\ \int \ln(x)\cdot 1\,dx &= \ln(x)\cdot x - \int \frac{1}{x}\cdot x\,dx \\ &= x\ln(x) - \int 1\,dx \\ &= x\ln(x) - x + C\end{aligned}$$

6.4.7 u-Substitution

Integration using u-substitution is a very versatile method. In some ways, it can be referred to as the reverse chain rule. It can be used when one part of a function is the derivative of another. A good way to explain this method is through an example.

Find the indefinite integral:

$$\int 2x\cos(x^2)\,dx.$$

Notice that:

$$\frac{d}{dx}x^2 = 2x.$$

We can apply u-substitution. Let $u = x^2$, then implicitly differentiate:

$$\begin{aligned} u &= x^2 \\ \frac{d}{dx}u &= \frac{d}{dx}x^2 \\ \frac{du}{dx} &= 2x \\ du &= 2x\,dx \quad * \end{aligned}$$

*Note that in this step, both sides were multiplied by dx. While this is usually unorthodox, it is allowed, and helps in this situation.

Returning back to the original function, notice that:

$$\int \cos(\underbrace{x^2}_{u}) \cdot \underbrace{2x\,dx}_{du}.$$

Now substitute and solve:

$$\begin{aligned} \int \cos u\,du &= \sin u + C \\ &= \sin(x^2) + C \end{aligned}$$

* * * * *

Sometimes, we have to multiply the integral by an extra value to make u-substitution work. For example, find the definite integral:

$$\int \sin(3x+5)\,dx.$$

Let $u = 3x + 5$, therefore $du = 3\,dx$. To balance out the 3 in du, we must divide the integral by 3.

$$\begin{aligned}\frac{1}{3}\int \sin u\,du &= \frac{1}{3}\left(-\cos(u)\right) + C \\ &= -\frac{\cos(3x+5)}{3} + C\end{aligned}$$

6.4.8 Partial Fractions

Basically breaking up a fraction into parts to make it easier to antidifferentiate. It is best to explain through an example:

Find the indefinite integral:

$$\int \frac{2x+3}{(x+1)(x+2)}\,dx.$$

The fraction can be split up into two parts:

$$\begin{aligned}\frac{2x+3}{(x+1)(x+2)} &= \frac{A}{x+1} + \frac{B}{x+2} \\ &= \frac{A(x+2) + B(x+1)}{(x+1)(x+2)}.\end{aligned}$$

Next, solve for A and B:

$$\begin{aligned}2x + 3 &= A(x+2) + B(x+1) \\ &= Ax + 2A + Bx + B \\ &= (A+B)x + 2A + B\end{aligned}$$

This can be broken down into two equations:

$$\begin{cases} A + B = 2 \\ 2A + B = 3 \end{cases}$$

$$\therefore A = 1,\ B = 1$$

Returning back to the original problem,

$$\begin{aligned}\int \frac{2x+3}{(x+1)(x+2)}\,dx &= \int \frac{1}{x+1} + \frac{1}{x+2}\,dx \\ &= \int \frac{1}{x+1}\,dx + \int \frac{1}{x+2}\,dx \\ &= \ln|x+1| + \ln|x+2|\end{aligned}$$

6.4.9 Other Integration Methods

Some other methods for integration include:

- **Long division**, when encountering a fraction with an equal degree numerator and denominator, just divide. This is the most useful when other methods like u-substitution does not work. For example,

$$\frac{2x+7}{x+3} = 2 + \frac{1}{x+3}.$$

- **Completing the square**, when encountering a function that may seem difficult to integrate. By completing the square, we can hopefully rearrange the function to be one that follows a pattern. For example, find the definite integral:

$$\int \frac{1}{6x^2+36x+78}\,dx.$$

  First completing the square in the denominator:

$$\begin{aligned}\frac{1}{6x^2+36x+78} &= \frac{1}{6}\cdot\frac{1}{x^2+6x+13} \\ &= \frac{1}{6}\cdot\frac{1}{(x+3)^2+4}\end{aligned}$$

  Notice that this function now resembles the function that integrates into an arctan

(see here).

$$\begin{aligned}\int \frac{1}{6x^2+36x+78}\,dx &= \int \frac{1}{6}\cdot\frac{1}{(x+3)^2+4}\,dx \\ &= \frac{1}{6}\int \frac{1}{(x+3)^2+2^2}\,dx \\ &= \frac{1}{6}\cdot\frac{1}{2}\arctan\left(\frac{x+3}{2}\right) \\ &= \frac{1}{12}\arctan\left(\frac{x+3}{2}\right)\end{aligned}$$

6.5 Solving Definite Integrals

Solving definite integrals involves just a few steps. First, antidifferentiate, then find the difference between the upper bound evaluated at the function and the lower bound evaluated at the function.

Example:

$$\begin{aligned}\int_{27}^{-1} -8\sqrt[3]{x}\,dx &= \left[-6\sqrt[3]{x^4}\right]_{27}^{-1} \\ &= -6\sqrt[3]{(-1)^4} - \left(-6\sqrt[3]{(27)^4}\right) \\ &= -6+486 \\ &= 480\end{aligned}$$

If the two endpoints of the interval are the same, then the value of the definite integral would be 0:

$$\int_a^a f(x)\,dx = 0.$$

6.6 Determining Improper Integrals

Improper integrals are definite integrals that do not cover a finite area.

One type of improper integral occurs when at least one of the endpoints is infinity. For example:

$$\int_1^\infty \sqrt{x}\,dx \quad OR \quad \lim_{a\to\infty}\int_1^a \sqrt{x}\,dx.$$

The other type of improper integral occurs when the function is undefined at at least one of the endpoints (asymptote). For example:

$$\int_0^1 \frac{1}{x}\,dx \quad OR \quad \lim_{a\to 0}\int_a^1 \frac{1}{x}\,dx.$$

When limits evaluate to a finite value, they **converge**. If they evaluate to infinity, they **diverge**.

Solving improper integrals is very similar to solving definite integrals, just this time we have to use limits. Examples:

- Endpoint at infinity.

$$\begin{aligned}
\int_{-1}^\infty \frac{1}{x^2}\,dx &= \lim_{a\to\infty}\int_{-1}^a \frac{1}{x^2}\,dx \\
&= \lim_{a\to\infty}\left[-\frac{1}{x}\right]_{-1}^a \\
&= \lim_{a\to\infty}\left(-\frac{1}{-1} - \left(-\frac{1}{a}\right)\right) \\
&= \lim_{a\to\infty}\left(1+\frac{1}{a}\right) \\
&= 1+0 \\
&= 1
\end{aligned}$$

- Undefined endpoint.

$$\begin{aligned}\int_0^5 \frac{1}{\sqrt{x}}\,dx &= \lim_{a\to 0}\int_a^5 \frac{1}{\sqrt{x}}\,dx \\ &= \lim_{a\to 0}\left[2\sqrt{x}\right]_a^5 \\ &= \lim_{a\to 0}\left(2\sqrt{5}-2\sqrt{a}\right) \\ &= 2\sqrt{5}-0 \\ &= 2\sqrt{5}\end{aligned}$$

7 Differential Equations

Differential equations involve functions and their derivatives. Unlike algebraic equations who evaluate to numbers or values, differential equations evaluate to a function or class (several) functions.

7.1 Modelling Differential Equations

When interpreting words to turn into a differential equations, there are a few keywords that should be looked out for. Listed below are some of the more common ones (examples from Khan Academy):

- **Proportional**: means that the rate of change is equal to some constant k multiplied by what the rate of change is proportional to.

  A habitat of prairie dogs can support m dogs at most. The habitat's population, p, grows proportionally to the product of the current population and the

difference between m and p.

$$\frac{dp}{dt} = kp(m - p)$$

- **Shrinks, decays, melts, decreases, etc**: any word that suggests something is getting smaller, the rate of change would be equal to some constant k multiplied by what the rate of change is proportional to, but negative.

  A radioactive material decays at a rate of change proportional to the current amount, Q, of the material.

$$\frac{dQ}{dt} = -kQ$$

- **Inversely proportional**: means that the rate of change is equal to the inverse of some constant k multiplied by what the rate of change is proportional to.

  A chemical is diluted out of a tank by pumping pure water into the tank and pumping the existing solution out of it, so the volume at any time t is $20 + 2t$. The amount z of chemical in the tank decreases at a rate proportional to z and inversely proportional to the volume of solution in the tank.

$$\frac{dz}{dt} = -\frac{kz}{20 - 2t}$$

- **Fraction of ...** : usually means that the rate of change is equal to some constant k multiplied by one minus what the rate of change is proportional to.

  In one kind of chemical reaction, unconverted reactants change into converted reactants. The fraction a of reactants that have been converted increases at a rate proportional to the product of the fraction of converted reactants and the fraction of unconverted reactants.

$$\frac{da}{dt} = ka(1 - a)$$

7.2 Slope Fields

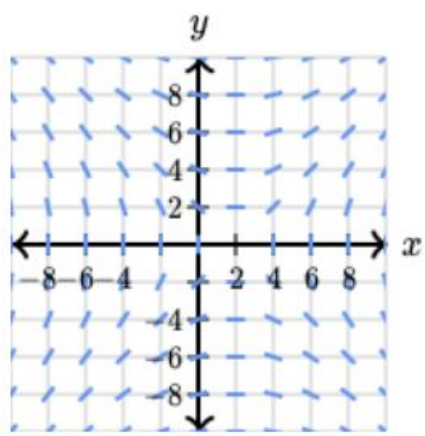

Figure 15: source

Slope fields area away to verify a class of answers to differential equations that are solved explicitly. When the equation is not solvable explicitly, slope fields provide a way to solve them graphically. Slope fields can show all the different slopes of an equation at all different points on a plane. For example, the slope field for the differential equation $\frac{dy}{dx} = \frac{x-2}{y}$ would look like this:

We can confirm that this slope field belongs to the above equation by testing a few points. For example:

- At $(0, 0)$, $\frac{dy}{dx} = \frac{-2}{0}$, or undefined. This is seen in the slope field by a vertical line, matching the undefined slope.
- At $(2, 2)$, $\frac{dy}{dx} = \frac{0}{2}$. This is seen in the slope field by a horizontal line, matching the slope of 0.
- At $(-6, 5)$, $\frac{dy}{dx} = \frac{-8}{5}$. This is seen in the slope field by a line with a negative slope. (It isn't necessary to confirm the slope 100%, it is sufficient to use an approximation.)

7.3 Approximation Using Euler's Method

Euler's method can be used to approximate solutions to otherwise unsolvable differential equations. It's general idea involves solving for $\frac{dy}{dx}$ at one point, then extending the slope over a Δx, to find the next point to approximate at. At this next point we repeat the steps until we reach the point we hope to achieve.

The steps for approximating the next point given a differential equation and a change in x (Δx) goes as follows:

$$f(x_{n+1}) = f(x_n) + \left.\frac{dy}{dx}\right|_n \cdot \Delta x.$$

Example: Given $\frac{dy}{dx} = 2x - 3y$ and $f(-1) = 1$, approximate $f(3)$ using 4 equal steps.

First, find Δx.

$$\begin{aligned}\Delta x &= \frac{x_n - x_0}{\text{steps}} \\ &= \frac{3-(-1)}{4} \\ &= 1\end{aligned}$$

Next, set up a table with what we know so far, using steps of Δx:

n	x	$f(x)$	$\frac{dy}{dx}$
0	-1	1	-5
1	0	?	
2	1		
3	2		
4	3		

To solve for the value of the box marked by a '?', apply the formula.

$$f(x_{n+1}) = f(x_n) + \left.\frac{dy}{dx}\right|_n \cdot \Delta x$$

$$f(x_1) = f(x_0) + \left.\frac{dy}{dx}\right|_0 \cdot \Delta x$$

$$= 1 + (-5) \cdot 1$$

$$= -4$$

Rinse and repeat these steps for the remaining of the boxes to fill in the table.

n	x	$f(x)$	$\frac{dy}{dx}$
0	-1	1	-5
1	0	-4	12
2	1	8	-22
3	2	-14	46
4	3	32	

Using Euler's Method, we have approximated $f(3) = 32$.

7.4 Separable Differential Equations

A separable differential means that the variables can be separated. In other words, the x's can be rearranged to be with the other x's, and the y's can be rearranged to be with the other y's. Doing so makes it possible to separately integrate the two sides of the equation.

Note that not all differentiable equations are separable. For an equation to be separable, it must be the product or quotient of $f(x)$ and $g(y)$. For example,

$$\frac{dy}{dx} = f(x)g(y) \quad \text{or} \quad \frac{dy}{dx} = \frac{g(y)}{f(x)}$$

are separable.

Listed below are a few examples of separable and non-separable differential equations.

1. $\frac{dy}{dx} = 3x + 4y$

   This equation is not separable, as it is the sum of two functions.

2. $\frac{dy}{dx} = 2^{x-y}$

   This equation is separable. It can be rearranged to be the quotient of a $f(x)$ and a $g(y)$.

$$\begin{aligned} 2^{x-y} &= 2^x \cdot 2^{-y} \\ &= \frac{2^x}{2^y}. \end{aligned}$$

3. $\frac{dy}{dx} = 5y - x^2y$

   This equation is separable. It can be factored to be the product of a $f(y)$ and a $g(x)$.

$$5y - x^2y = y(5 - x^2).$$

7.4.1 General Solutions

A general solution to a differential equation would take into consideration the entire class of possible solutions. This means that we have to add a constant, C, to the end of the function.

Here is an example:

$$\frac{dy}{dx} = e^x y^2.$$

The first step would be to separate the equation. This is the same as rearranging the equation into the form of $f(y)\,dy = g(x)\,dx$. Normally, it is not orthodox to separate dy and dx to rearrange them. However, in separable differential equations this is allowed.

$$\frac{dy}{dx} = e^x y^2$$

$$y^2 \frac{dy}{dx} = e^x$$

$$y^2\,dy = e^x\,dx$$

Next, take the integral of both sides. If the left and right hand sides are equal, their indefinite integrals would also be equal.

$$\int y^2\,dy = \int e^x\,dx$$

$$\frac{y^3}{3} = e^x + C$$

Notice that we only need to add a constant to one side, as adding a constant to both sides would be redundant.

The final step is to rearrange the equation and solve for y.

$$\frac{y^3}{3} = e^x + C$$

$$y^3 = 3\left(e^x + C\right)$$

$$y = \sqrt[3]{3\left(e^x + C\right)}$$

7.4.2 Particular Solutions

Particular solutions to differential equations would be solving for the constant, C, as well. *Particular* means we are solving for a specific equation, not an entire class of them.

Here is an example:

$$f'(x) = \frac{16}{x^2},\ f(-2) = 0.$$

Find $f(4)$.

The first step is to solve for the class of functions that work for the differential equation.

$$\frac{dy}{dx} = \frac{16}{x^2}$$

$$dy = \frac{16}{x^2}\,dx$$

$$\int 1\,dy = \int \frac{16}{x^2}\,dx$$

$$y = -\frac{16}{x} + C$$

Next, we can plug in the given value to solve for C.

$$f(-2) = 0$$

$$-\frac{16}{-2} + C = 0$$

$$8 + C = 0$$

$$C = -8$$

This leaves us with the specific function:

$$f(x) = -\frac{16}{x} - 8.$$

Finally, solve for the unknown y by plugging in its given x.

$$f(4) = -\frac{16}{4} - 8$$

$$= -4 - 8$$

$$= -12$$

7.5 Exponential Model Equations

Exponential model equations means that the differential equation will have to deal with exponents in one way or another. If the equation is separable, it can still be solved

in the same way.

Examples:

1. Solve for $g(x)$, given:

$$g'(x) = -4g(x)\,, \text{ and } g(-2) = 12.$$

The first step is to find the general solution for $g(x)$.

$$\begin{aligned} g'(x) &= -4g(x) \\ \frac{dy}{dx} &= -4y \\ \frac{1}{y}\,dy &= -4\,dx \\ \int \frac{1}{y}\,dy &= \int -4\,dx \\ \ln|y| &= -4x + C \\ y &= e^{-4x+C} \end{aligned}$$

The next step would be to solve for C, in order to find the particular solution for $g(x)$. It may be easier to do so if we first rearrange the equation a bit.

$$\begin{aligned} y &= e^{-4x+C} \\ &= e^{-4x} \cdot e^{C} \\ &= C \cdot e^{-4x} \quad * \end{aligned}$$

*Note that e to the power of an arbitrary constant will still be a constant.

$$\begin{aligned} g(-2) &= 12 \\ &= C \cdot e^{-4\cdot -2} \\ C \cdot e^{8} &= 12 \\ C &= 12e^{-8} \end{aligned}$$

Putting everything together,

$$\begin{aligned}\therefore g(x) &= e^{-4x} \cdot 12e^{-8} \\ &= 12e^{-4x-8}\end{aligned}$$

2. The number of barrels of oil a certain company exports annually increases at a rate that is proportional at any time to the number of barrels they export at that time. The company exported 5.4 million barrels annually initially, and it exported 10.8 million barrels annually after 6 years.

   How many million barrels of oil did the company export after 10 **years?** Round your answer to the nearest whole number.

   We first have model the differential equation. Let B be the number of millions of barrels of oil, let t be the number of years, and let k be an arbitrary number. The differential equation can be modelled as:

$$\frac{dB}{dt} = kB.$$

   We recognize that this is a separable differential equation, so we can solve for $B(t)$.

$$\begin{aligned}\frac{dB}{dt} &= kB \\ \frac{1}{B}\,dB &= k\,dt \\ \int \frac{1}{B}\,dB &= \int k\,dt \\ \ln|B| &= kt + C \\ B(t) &= e^{kt+C} \\ &= C \cdot e^{kt}\end{aligned}$$

We can use the two given values, $B(0) = 5.4$ and $B(6) = 10.8$, to solve for C and k.

$$\begin{aligned} B(0) &= 5.4 \\ C \cdot e^{0k} &= 5.4 \\ C &= 5.4 \end{aligned}$$

$$\begin{aligned} B(6) &= 10.8 \\ 5.4 \cdot e^{6k} &= 10.8 \\ e^{6k} &= 2 \\ 6k &= \ln 2 \\ k &= \frac{\ln 2}{6} \end{aligned}$$

Putting everything together and solving for $B(10)$:

$$\begin{aligned} B(t) &= 5.4 \cdot e^{\frac{\ln 2}{6} t} \\ B(10) &= 5.4 \cdot e^{10 \cdot \frac{\ln 2}{6}} \\ &\approx 17 \end{aligned}$$

The company will be making approximately 17 million barrels of oil in 10 years.

7.6 Logistic Growth Model Equations

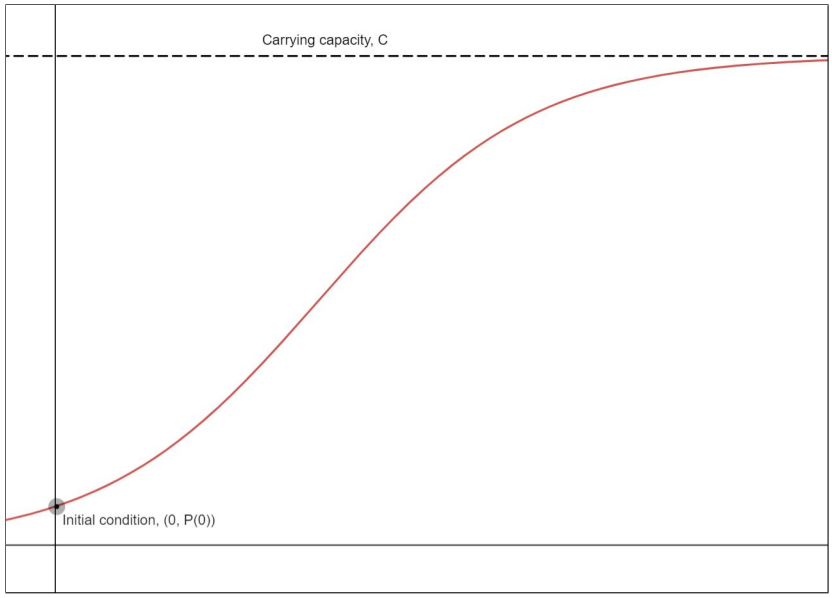

Figure 16: Logistic Equation, $P(t)$

Examples:

A logistic model is an s-shaped curve that starts by growing rapidly before slowing down as it approaches its *carrying capacity*. It can be used to represent population.

The change in population is proportional to the product of the population at the time, P, and the difference between 1 and the current population, P, over the carrying capacity, C. (Figure 14)

$$\frac{dP}{dt} = kP\left(1 - \frac{P}{C}\right)$$

1. Find the carrying capacity of the following logistic growth:

$$\frac{dP}{dt} = \frac{1}{50}P(35000 - P).$$

For any logistic model P, $\frac{dP}{dt}$ will approach 0 at the carrying capacity.

$$\frac{dP}{dt} = 0$$

$$\frac{1}{50}P(35000 - P) = 0$$

$$P = 0,\ 35000$$

$P = 0$ is the lower limit for P, so $P = 35000$ is the carrying capacity.

2. At what value N does the following logistic model grow the quickest?

$$\frac{dN}{dt} = N\left(0.1 - \frac{N}{1800000}\right)$$

The point at which the logistic equation grows the quickest would be at its point of inflection. This is when the derivative changes from increasing to decreasing. (When second derivative is 0.) It can be noticed that the graph of the first derivative is parabolic. In order to find the N value of the maximum of the first derivative, we can find its zeroes then take their average.

$$N\left(0.1 - \frac{N}{1800000}\right) = 0$$

$$N = 0,\ 180000$$

Taking the average of the zeroes,

$$N = \frac{0 + 180000}{2}$$

$$= 90000$$

Therefore, the model is growing the quickest at $N = 90000$.

8 Applications of Integration

8.1 Average of a Function Over an Interval

The average of a function over an interval is equal to the sum of all its y values divided by the length of the interval. This sum is the same thing as the area under the curve, or the definite integral over the interval.

$$f_{avg} = \frac{1}{b-a}\int_a^b f(x)\,dx$$

8.2 Particle Motion (Position, Velocity and Acceleration)

Similar to how derivatives can be used to derive velocity from position or acceleration from velocity, integrals can be used to go the other way around.

$$\int a(t) = v(t)$$
$$\int v(t) = p(t)$$

There are three possible types of problems that involve velocity and position and require integrals.

- **Displacement**

  Displacement is essentially the distance from a particle's starting point to its current position. If it moves forward then back again, it would not count the distance it travelled back.

  $$\int_a^b v(x)\,dx$$

- **Total distance**

  Total distance a particle has taken to get from one point to another. If a particle moves forward then back again, it would count both distances.

  $$\int_a^b |v(x)|\,dx$$

- **Actual position**

  The actual position is where the particle is at given a specific time, b.

  $$p(b) = v(a) + \int_a^b v(x)\,dx$$

Example problems:

1. A particle with velocity $v(t) = 3\sqrt{t}$, where t is seconds, moves in a straight line. How far does the particle move from $t = 1$ to $t = 4$?

   This problem is asking for the particle's total distance travelled, as hinted by "how far does the particle move" rather than "how far is the particle from its starting position."

$$\begin{aligned}\int_1^4 |3\sqrt{t}|\,dx &= \left[2t^{\frac{3}{2}}\right]_1^4 \\ &= 16 - 2 \\ &= 14\end{aligned}$$

   The particle moves 14 units from $t = 1$ to $t = 3$.

2. As a particle moves along the number line, its position at time t is $s(t)$ its velocity is $v(t)$ and its acceleration is $a(t) = 12t - 4$. If $v(2) = 4$ and $s(0) = 1$, what is $s(1)$.

   The first step in this problem is solving for the particular $v(t)$.

$$\begin{aligned}v(t) &= \int a(t)\,dt \\ &= \int 12t - 4\,dt \\ &= 6t^2 - 4t + C\end{aligned}$$

   Solving for C:

$$\begin{aligned}v(2) &= 4 \\ 24 - 8 + C &= 4 \\ C &= -12 \\ v(t) &= 6t^2 - 4t - 12\end{aligned}$$

The problem is asking for the actual position of the particle at $t = 1$.

$$\begin{aligned} s(1) &= s(0) + \int_0^1 v(t)\,dt \\ &= 1 + \int_0^1 6t^2 - 4t - 12\,dt \\ &= 1 + \left[2t^3 - 2t^2 - 12t\right]_0^1 \\ &= 1 - 12 + 0 \\ &= -11 \end{aligned}$$

The position of the particle at $t = 1$ is -11 units.

8.3 Accumulation Problems

Accumulation is something's net change, usually a quantity. Given a rate of change, we can find the value using integrals. The net change of a quantity $f(t)$ from time a to b is:

$$\int_a^b f'(t)\,dt.$$

This can also be used to find the quantity of something after an interval, giving a starting point.

$$f(b) = f(a) + \int_a^b f'(t)\,dt$$

Examples:

1. The water level of a strait is changing at a rate of $\frac{3}{2}\sin\left(2 - \frac{t}{2}\right)\big)$ centimeters per hour (where t is hours since midnight). Approximate how much the water level changes from $t = 1$ to $t = 3$ (round to nearest whole number).

   Let $r(t) = \frac{3}{2}\sin\left(2 - \frac{t}{2}\right)\big)$. A key point to realize is that this function is the *rate of change* of the water level, not the water level itself. So to find the change in

water level we can use:

$$\int_1^4 r(t)\,dt.$$

$$\begin{aligned}\int_1^4 \frac{3}{2}\sin\left(2-\frac{t}{2}\right)\,dt &= \left[3\cos\left(2-\frac{t}{2}\right)\right]_1^4 \\ &= 3\cos(0) - 3\cos\left(\frac{3}{2}\right) \\ &\approx 2.8\end{aligned}$$

The water level rises by approximately 2.8 centimetres from $t = 1$ to $t = 4$.

8.4 Area Between Curves

8.4.1 Curves as Functions of x

The most basic type of area between a curve is the area under a single curve. The area under the curve $f(x)$ over the interval $[a, b]$ is the same as:

$$\int_a^b f(x)\,dx.$$

For example, what is the area under the curve of $\cos(x)$ from 0 to $\frac{\pi}{2}$?

$$\begin{aligned}\int_0^{\frac{\pi}{2}} \cos(x)\,dx &= [\sin(x)]_0^{\frac{\pi}{2}} \\ &= 1 - 0 \\ &= 1\end{aligned}$$

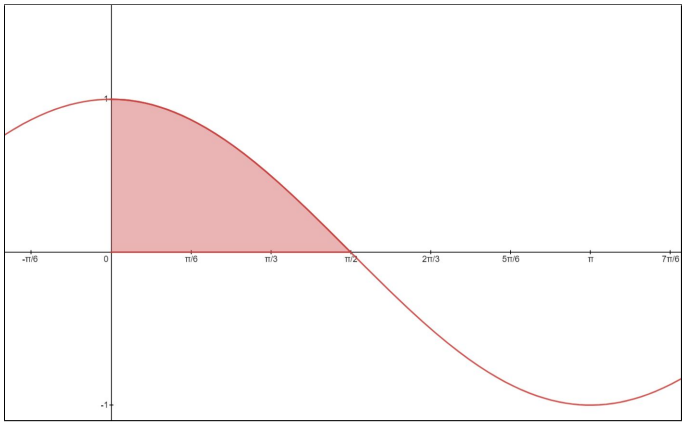

Figure 17: Area under the curve of $\cos(x)$ over $x \in [0, \frac{\pi}{2}]$

This area is the same as the shaded area in Figure 15:

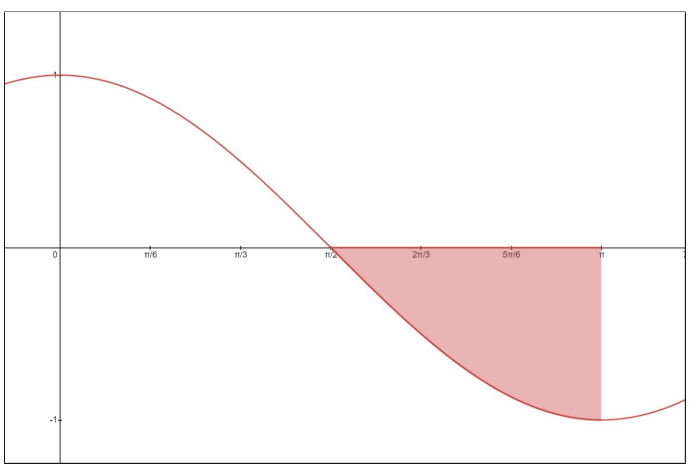

Figure 18: Area under the curve of $\cos(x)$ over $x \in [\frac{\pi}{2}, \pi]$

* * * * *

The area under the curve can also be negative if it is under the x axis. An example of this is the area under the curve of $\cos(x)$ from $\frac{\pi}{2}$ to π. (See Figure 16.)

$$\int_{\frac{\pi}{2}}^{\pi} \cos(x)\, dx = [\sin(x)]_{\frac{\pi}{2}}^{\pi}$$

$$= 0 - 1$$

$$= -1$$

When finding the area between two curves, the first step is to draw out the graphs and see which one of the two is "on top." If $f(x)$ is the curve on top and $g(x)$ is the curve under, the area between the curves would be:

$$\int_a^b f(x) - g(x)\, dx.$$

Sometimes the question may require finding the endpoints of the interval by solving for the points of intersection between the two functions.

Examples:

1. What is area of the region between the two graphs $f(x) = x^2 + 2x + 2$ and $g(x) = 2x^2 + 3x - 4$?

   The first step is to find the endpoints of the region, which would be the points of intersection of the two functions.

$$\begin{aligned} x^2 + 2x + 2 &= 2x^2 + 3x - 4 \\ x^2 + x - 6 &= 0 \\ (x+3)(x-2) &= 0 \\ x &= -3,\ 2 \end{aligned}$$

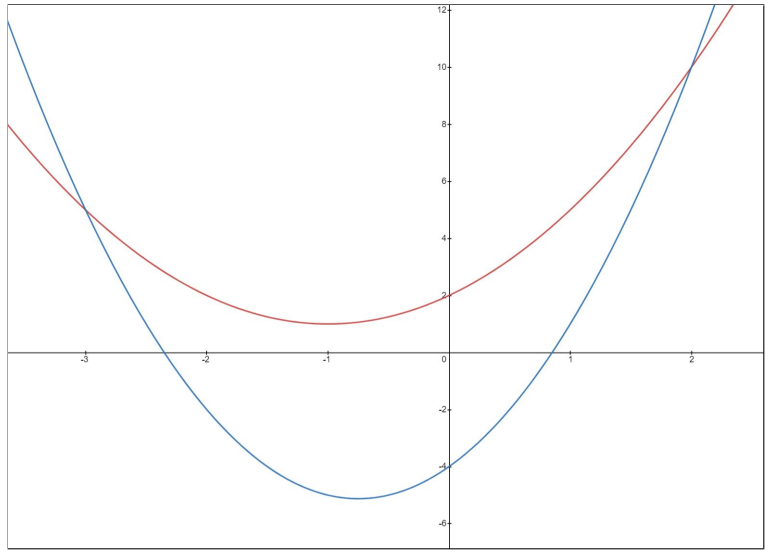

Figure 19: $f(x)$ (top), and $g(x)$ (bottom)

   Next, plot the two graphs to see which one is on top. (Figure 17.)

From the graph, we see that $f(x) \geq g(x) \, \forall \, x \in [-3, 2]$. This means we have to solve for:

$$\int_{-3}^{2} (f(x) - g(x)) \, dx.$$

$$\begin{aligned}
\int_{-3}^{2} (f(x) - g(x)) \, dx &= \int_{-3}^{2} \left(x^2 + 2x + 2 - 2x^2 - 3x + 4\right) \, dx \\
&= \int_{-3}^{2} -x^2 - x + 6 \\
&= \left[-\frac{x^3}{3} - \frac{x^2}{2} + 6x \right]_{-3}^{2} \\
&= -\frac{8}{3} - 2 + 12 - 9 + \frac{9}{2} + 18 \\
&= \frac{125}{6}
\end{aligned}$$

Therefore the area enclosed by the curves of the graphs is $\frac{125}{6}$.

2. What is the area of the region between the two graphs $f(x) = \sqrt{x+7}$ and $g(x) = 0.5(x+7)$?

The first step is to find the endpoints of the region, which are the points of intersection of the two functions.

$$\begin{aligned}
\sqrt{x+7} &= 0.5(x+7) \\
x+7 &= 0.25(x+7)^2 \\
0.25(x+7)^2 - (x+7) &= 0(x+7)\,(0.25(x+7)-1) \qquad = 0x+7 = 0,\ 4 \\
x &= -7,\ -3
\end{aligned}$$

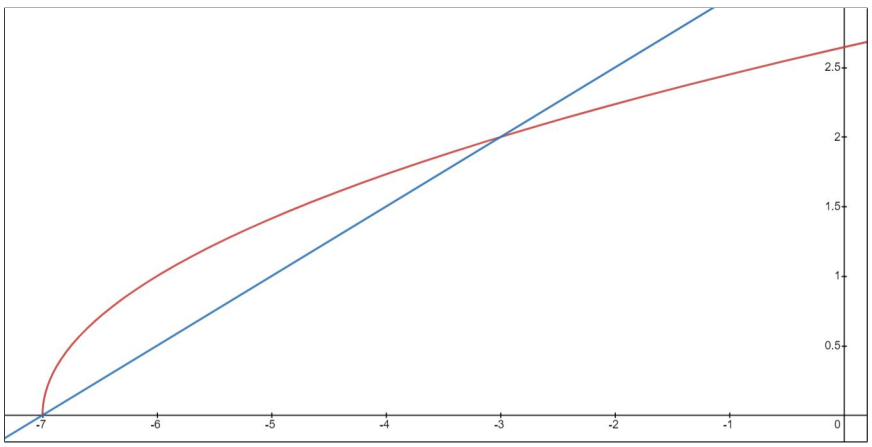

Figure 20: $f(x)$ (top), and $g(x)$ (bottom)

Next, plot the two graphs to see which one is on top. (Figure 18.)

From the graph, we see that $f(x) \geq g(x)\,\forall\, x \in [-3, 2]$. This means we have to solve for:

$$\int_{-7}^{-3} (f(x) - g(x))\ dx.$$

$$\begin{aligned}
\int_{-7}^{-3} (f(x) - g(x))\ dx &= \int_{-7}^{-3} \sqrt{x+7} - 0.5(x+7) \\
&= \left[\frac{2(x+7)^{\frac{3}{2}}}{3} - \frac{(x+7)^2}{4} \right]_{-7}^{-3} \\
&= \frac{16}{3} - 4 - 0 \\
&= \frac{4}{3}
\end{aligned}$$

Therefore the area enclosed by the curves of the graphs is $\frac{4}{3}$.

8.4.2 Curves as Functions of y

Finding the area between two functions of y is as simple as integrating in terms of y. Its steps are no different than those for functions of x. The one difference is that the graph on the *left* should be subtracted from the graph on the *right*.

Example: Find the area between the two curves $f(y) = 2y^2 + 19y + 18$ and $g(y) = 7y + 18$.

First find the points of intersection for the upper and lower bound of the integral.

$$\begin{aligned}
2y^2 + 19y + 18 &= 7y + 18 \\
2y^2 + 12y &= 0 \\
y^2 + 6y &= 0 \\
y(y+6) &= 0 \\
y &= -6,\ 0
\end{aligned}$$

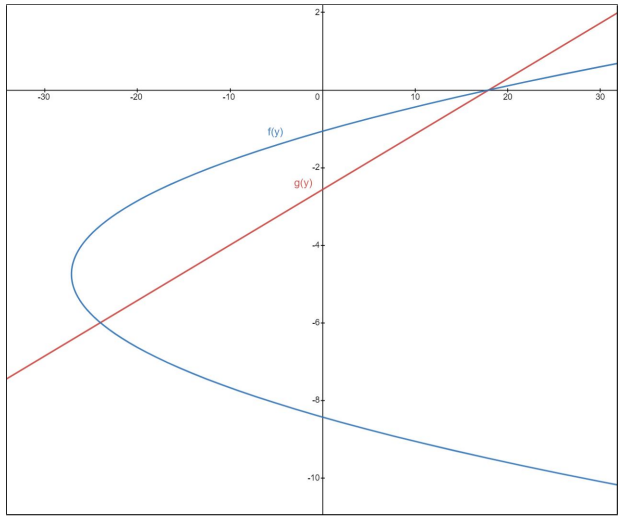

Figure 21: $f(y)$ (left), and $g(y)$ (right)

Next, draw the graphs to see which one is on the left and which one is on the right. (Figure 19.)

From the graph we see that $g(y)$ is on the right of $f(y)$, so the area between the curves will be:

$$\int_{-6}^{0} g(y) - f(y)\, dy.$$

Putting everything together and solving:

$$\begin{aligned}
\int_{-6}^{0} g(y) - f(y)\, dy &= \int_{-6}^{0} 7y + 18 - (2y^2 + 19y + 18)\, dy \\
&= \int_{-6}^{0} -2y^2 - 12y\, dy \\
&= \left[-\frac{2y^3}{3} - 6y^2 \right]_{-6}^{0} \\
&= 0 - 0 + \frac{432}{3} - 216 \\
&= -72
\end{aligned}$$

8.5 Volumes with Cross Sections

Definite integrals can also be used to find the volumes of 3D shapes. The sections below highlight a few of the more common methods in finding such volumes.

8.5.1 Square and Rectangle Cross Sections

Given two functions, $f(x)$ and $g(x)$, where $f(x) \geq g(x) \, \forall \, x \in [a, b]$. If the graph was then extended to the z axis with a given height h, such that all cross sections were rectangles, the volume of this figure would be:

$$\int_a^b [f(x) - g(x)] \cdot h \, dx.$$

If the cross sections were square then the height would be the same as the base, therefore the volume would be:

$$\int_a^b [f(x) - g(x)]^2 \, dx.$$

The same formula would work with functions in respect to y.

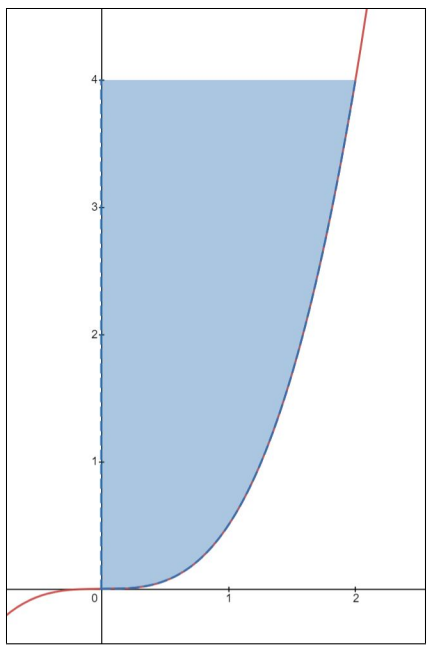

Figure 22: region R, shaded

For example, let R be the region enclosed by $y = \frac{x^3}{2}$, $y = 4$, and the y axis (Figure 20). Region R is the base of a solid. For each y-value, the cross section of the solid taken *perpendicular* to the y-axis is a rectangle whose base lies in R and whose height is $\frac{y}{2}$. **What is the definite integral needed to find the volume of the solid?**

Region R is between the function and the y-axis, so in order to find its area with a definite integral we first need to convert the function to be in terms of y.

$$y = \frac{x^3}{2}$$

$$x = \sqrt[3]{2y}$$

We can now plug everything in to the formula to find the definite integral needed to find the volume.

$$\begin{aligned} V &= \int_a^b [f(y) - g(y)] \cdot h \, dy \\ &= \int_0^4 \left[\sqrt[3]{2y} - 0 \right] \cdot \frac{y}{2} \, dy \\ &= \int_0^4 \sqrt[3]{2y} \cdot \frac{y}{2} \, dy \end{aligned}$$

8.5.2 Triangle and Semi-circle Cross Sections

If the cross section of a shape is a triangle or semi-circle, the formula is very similar to that of a rectangle or square.

For a triangle with height h, the formula is:

$$\int_a^b [f(x) - g(x)] \cdot \frac{h}{2} \, dx.$$

For a semi-circle with radius r, the formula is:

$$\int_a^b \pi \cdot [f(x) - g(x)]^2 \, dx.$$

8.5.3 Revolving Around Axis: Disc Method

When a shape is rotated or revolved around an axis to form a solid, its volume can be split up into an infinite amount of circles. The formula is then very similar to the area of a circle. Given $f(x) \geq g(x) \, \forall \, x \in [a, b]$, the area of the solid made by rotating the area between $f(x)$ and $g(x)$ around $g(x)$ would be:

$$\int_a^b \pi \left(f(x) - g(x)\right)^2 \, dx.$$

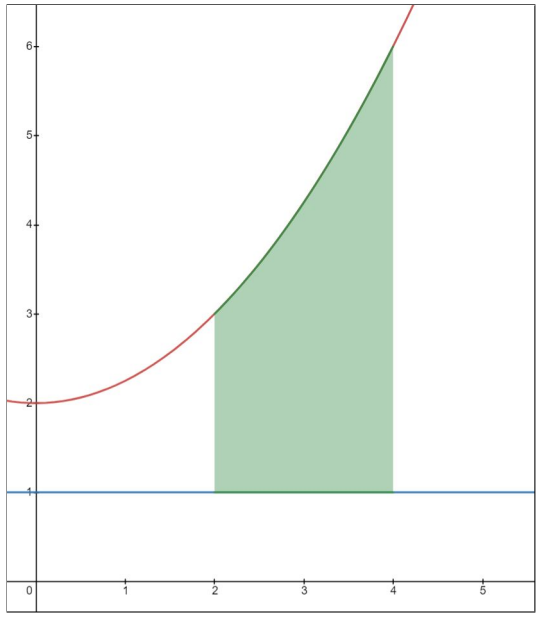

Figure 23: $f(x)$ (top), and $g(x)$ (bottom)

For example, find the volume of the solid made by revolving the area between $f(x) = \frac{x^2}{4} + 2$ and $g(x) = 1$ over the interval $[2, 4]$ around $g(x)$ (Figure 21).

$$\begin{aligned}
V &= \int_a^b \pi \left(f(x) - g(x)\right)^2 \, dx \\
&= \int_2^4 \pi \left(\frac{x^2}{4} + 2 - 1\right)^2 \, dx \\
&= \pi \int_2^4 \left(\frac{x^2}{4} + 1\right)^2 \, dx \\
&= \pi \int_2^4 \frac{x^4}{16} + \frac{x^2}{2} + 1 \, dx \\
&= \pi \left[\frac{x^5}{80} + \frac{x^3}{6} + x\right]_2^4 \\
&= \pi \left(\frac{412}{15} - \frac{56}{15}\right) \\
&= \frac{356}{15}\pi
\end{aligned}$$

Therefore the volume of the solid is $\frac{356}{15}\pi$.

8.5.4 Revolving Around Axis: Washer Method

When a shape that does not have side(s) perpendicular to one of the axis is rotated around another axis to form a solid, the washer method can be used to find the volume. The idea behind this method is to find the volume of the solid formed by the top line, and subtract the volume of the solid formed by the bottom line.

Given $f(x) \geq g(x) \, \forall \, x \in [a, b]$, rotating around $h(x)$, the formula is:

$$\pi \int_a^b \underbrace{(f(x) - h(x))^2}_{\text{solid formed by } f(x)} - \underbrace{(g(x) - h(x))^2}_{\text{solid formed by } g(x)} \, dx.$$

Example:

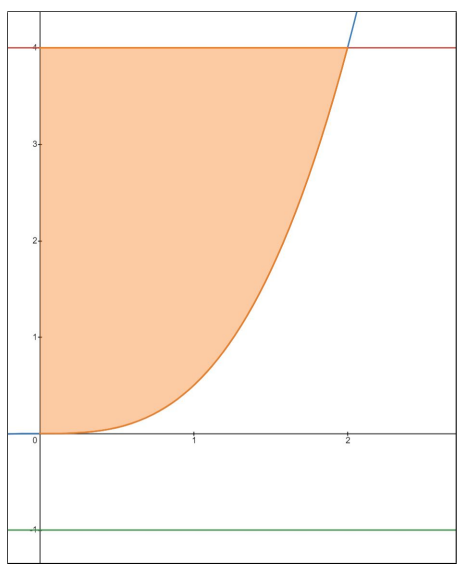

Figure 24: from top to bottom: $f(x)$, $g(x)$, $y = -1$

Let R be the region enclosed by $f(x) = 4$, $g(x) = \frac{x^3}{2}$ and the y axis (Figure 22). A solid is formed by rotating R around $y = -1$. What is the volume of this solid? ($f(x)$

and $g(x)$ intersect at $(2, 4)$.)

$$
\begin{aligned}
V &= \pi \int_a^b (f(x) - h(x))^2 - (g(x) - h(x))^2 \, dx \\
&= \pi \int_0^2 (4+1)^2 - \left(\frac{x^3}{2} + 1\right)^2 \, dx \\
&= \pi \int_0^2 24 - \frac{x^6}{4} - x^3 \, dx \\
&= \pi \left[24x - \frac{x^7}{28} - \frac{x^4}{4}\right]_0^2 \\
&= \pi \left(48 - \frac{128}{28} - 4\right) \\
&= \frac{276}{7}\pi
\end{aligned}
$$

Therefore the volume of the solid is $\frac{276}{7}\pi$.

8.6 Determining the Length of a Planar Curve

The equation for the length of a curve of $f(x)$ in between $[a, b]$ is:

$$\int_a^b \sqrt{1 + (f'(x))^2}\, dx.$$

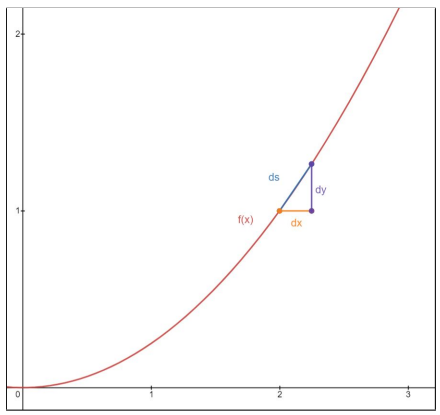

Figure 25: $f(x)$ split up into an infinite amount of ds's

This formula comes directly from Pythagorean's Theorem. Given a function $f(x)$, split the curve up into an infinite amount of small slants, each of which will be of length ds (Figure 23).

The length of $f(x)$ would then be:

$$\int ds.$$

According to Pythagorean's Theorem, we can rewrite this equation:

$$\begin{aligned} ds &= \sqrt{(dx)^2 + (dy)^2} \\ \int ds &= \int \sqrt{(dx)^2 + (dy)^2} \\ &= \int \sqrt{(dx^2)\left(1 + \frac{(dy)^2}{(dx)^2}\right)} \\ &= \int \sqrt{1 + \left(\frac{dy}{dx}\right)^2}\, dx \\ &= \int \sqrt{1 + (f'(x))^2}\, dx \end{aligned}$$

9 Parametric Equations, Polar Coordinates, and Vector-Valued Functions

---

Brief Refresher:

Parametric Equations are basically where both x and y are in terms of a third variable, usually t. For example:

$$y = 3t + 1$$

$$x = 1 - 4t$$

9.1 Derivatives of Parametric and Vector-Valued Functions

9.1.1 First Derivative

The key realization with taking the derivative of parametric functions is that:

$$\frac{dy}{dx} = \frac{\frac{dy}{dt}}{\frac{dx}{dt}}.$$

For example, find the derivative of the following parametric equation:

$$x = \cos(\pi - t)$$

$$y = \tan(2t)$$

The first step is to differentiate the two equations separately.

$$\frac{dx}{dt} = t\sin(\pi - t)$$

$$\frac{dy}{dt} = 2\sec(2t)$$

We can combine these two derivatives to get the derivative of the whole function.

$$\frac{dy}{dx} = \frac{\frac{dy}{dt}}{\frac{dx}{dt}}$$

$$= \frac{2\sec(2t)}{t\sin(\pi - t)}$$

9.1.2 Higher Order Derivatives

A higher order derivative of a parametric function is not just the derivative of the previous order derivative. It is actually taking the previous derivative with respect to t, then dividing by the derivative of x with respect to t.

For example, the second derivative would be:

$$\frac{d^2y}{dx^2} = \frac{\frac{d}{dt}\left(\frac{dy}{dx}\right)}{\frac{dx}{dt}}.$$

9.2 Arc Lengths of Curves by Parametric Equations

The arc length of a curve by a parametric equation is:

$$\int_a^b \sqrt{x'(t)^2 + y'(t)^2}\, dt.$$

The arc length of parametric equations is very similar to the arc length of a normal equation. Let dt by an infinitely small section of the curve, and let dy be its change in y and dx be its change in x.

$$\begin{aligned}
\text{Length} &= \int dt \\
&= \int \sqrt{(dx)^2 + (dy)^2} \\
&= \int \sqrt{\left(\frac{dx}{dt} \cdot dt\right)^2 + \left(\frac{dy}{dt} \cdot dt\right)^2} \\
&= \int \sqrt{(dt)^2 \left(x'(t)^2 + y'(t)^2\right)} \\
&= \int \sqrt{x'(t)^2 + y'(t)^2}\, dt
\end{aligned}$$

9.3 Derivatives of Vector-Valued Functions

The derivative of a vector valued function is just the derivative of its x component and its y component.

$$\vec{r}(t) = (x(t),\, y(t))$$

$$\vec{r}\,'(t) = (x'(t),\, y'(t))$$

Or in unit vector notation:

$$\vec{r} = x(t)\hat{\imath} + y(t)\hat{\jmath}$$

$$\vec{r}\,'(t) = x'(t)\hat{\imath} + y'(t)\hat{\jmath}$$

The same rule follows with higher order derivatives.

9.4 Motion Problems With Parametric and Vector-Valued Functions

The relation between position, velocity and acceleration in parametric and vector-valued functions is the same as in a normal function.

$$\vec{p}\,'(t) = \vec{v}(t)$$
$$\vec{v}\,'(t) = \vec{a}(t)$$

Something else to remember is that the *magnitude* of a vector valued function is written in the following notation:

$$||\vec{r}(t)||.$$

The value of the magnitude is:

$$\vec{a} = (b, c)$$
$$||\vec{a}|| = \sqrt{b^2 + c^2}$$

Examples:

1. A particle moves in the xy plane so that at any $t \geq 0$ its position vector is equal to $(2t^2 + 5,\ -t^3 + 4t^2)$. What is the magnitude of its acceleration vector at $t = 1$?

   The first step is to find the acceleration vector. This can be done by taking the derivative of the position vector twice.

$$\vec{p}(t) = (2t^2 + 5,\ -t^3 + 4t^2)$$
$$\vec{v}(t) = (4t,\ -3t^2 + 8t)$$
$$\vec{a}(t) = (4,\ -6t + 8)$$

Next we can plug in $t = 1$ and solve for the magnitude of $\vec{a}$.

$$\begin{aligned}\vec{a}(1) &= (4,\ 2)\\ ||\vec{a}(1)|| &= \sqrt{4^2 + 2^2}\\ &= 2\sqrt{5}\end{aligned}$$

Therefore the magnitude of the particle's acceleration at $t = 1$ is $2\sqrt{5}$.

2. A particle moves along the curve $y = 2x^2+2$ so that the x coordinate is increasing at a constant rate of 4 units per second. What is the magnitude of the particle's velocity vector (in units per second) when the particle is at the point (0, 2)?

   The magnitude of a particle's velocity vector is given by:

$$||(\frac{dx}{dt},\ \frac{dy}{dt})||.$$

   It is given in the question that the x coordinate is changing at a constant rate of 4 units per second. In other words, $\frac{dx}{dt} = 4$.

   We can differentiate the given function in respect to t to solve for $\frac{dy}{dt}$.

$$\begin{aligned}y &= 2x^2 + 2\\ \frac{d}{dt}[y] &= \frac{d}{dt}[2x^2 + 2]\\ \frac{dy}{dt} &= 4x\frac{dx}{dt}\\ &= 4 \cdot 0 \cdot 4\\ &= 0\end{aligned}$$

   Plugging everything in to solve for the magnitude:

$$\begin{aligned}||\vec{v}(t)|| &= ||(\frac{dx}{dt},\ \frac{dy}{dt})||\\ &= ||(4,\ 0)||\\ &= \sqrt{4^2 + 0^2}\\ &= 4\end{aligned}$$

Therefore the magnitude of the function's velocity vector is equal to 4.

3. A particle moving in the xy plane has velocity vector given by $v(t) = (2t^3,\, 3t^2)$ for time $t \geq 0$. At $t = 1$, the particle's position is $(3,\, 4)$. What is the particle's position at $t = 3$?

   The particle's position at $t = 3$ is given by its position at $t = 1$ plus its change in x and y, respectively.

$$p(3) = (3 + \Delta x,\, 4 + \Delta y)$$

   We can use integrals to solve for Δx and Δy.

$$\begin{aligned}\Delta x &= \int_1^3 2t^3\, dt \\ &= \left[\frac{t^4}{2}\right]_1^3 \\ &= \frac{81}{2} - \frac{1}{2} \\ &= 40\end{aligned}$$

   And now for Δy.

$$\begin{aligned}\Delta y &= \int_1^3 3t^2\, dt \\ &= \left[t^3\right]_1^3 \\ &= 27 - 1 \\ &= 26\end{aligned}$$

   Plugging everything in to the equation to solve for the particle's position at $t = 3$:

$$\begin{aligned}p(3) &= (3 + \Delta x,\, 4 + \Delta y) \\ &= (43,\, 30).\end{aligned}$$

   Therefore at $t = 3$, the particle is at $(43,\, 30)$.

9.5 Derivatives of Functions in Polar Coordinates

When finding the derivative of functions in polar coordinates, the one important thing to remember is that:

$$x = r\cos\theta$$

$$y = r\sin\theta$$

For example, given the polar curve $r = \frac{8}{\theta}$, what is the derivative of the y coordinate?

$$r = \frac{8}{\theta}$$

$$\begin{aligned} y &= r\sin\theta \\ &= \frac{8}{\theta}\cdot\sin\theta \end{aligned}$$

$$y'(\theta) = \frac{8\theta\cos(\theta) - 8\sin(\theta)}{\theta^2}$$

9.5.1 Tangent Lines in Polar Coordinates

The slope of the tangent line in polar coordinates is equal to the change in y divided by the change in x.

$$\begin{aligned} m &= \frac{dy}{dx} \\ &= \frac{\frac{dy}{d\theta}}{\frac{dx}{d\theta}} \end{aligned}$$

Another useful thing to remember is the point slope form for lines on a graph, which comes directly from the equation of the slope:

$$y - y_1 = m(x - x_1).$$

For example, given the polar curve $r = \sin^2(2\theta)$, what is the equation of the tangent line of the curve at $\theta = \frac{\pi}{4}$?

The first step is to find the slope of the line, which is given by:

$$\frac{dy}{dx}.$$

To find this we first need to find $\frac{dy}{d\theta}$ and $\frac{dx}{d\theta}$.

$$\begin{aligned} y &= r\sin\theta \\ &= \sin^2(2\theta)\sin\theta \end{aligned}$$

$$\begin{aligned} y' &= 2\cdot 2\sin(2\theta)\cos(2\theta)\sin\theta + \cos\theta\sin^2(2\theta) \\ &= 2\sin(4\theta)\sin\theta + \cos\theta\sin^2(2\theta) \quad \text{(sum trig rule)} \end{aligned}$$

And now $\frac{dx}{d\theta}$.

$$\begin{aligned} x &= r\cos\theta \\ &= \sin^2(2\theta)\cos\theta \end{aligned}$$

$$\begin{aligned} x' &= 2\cdot 2\sin(2\theta)\cos(2\theta)\cos\theta - \sin\theta\sin^2(2\theta) \\ &= 2\sin(4\theta)\cos\theta - \sin\theta\sin^2(2\theta) \end{aligned}$$

Now combining the two derivatives and evaluating at $\theta = \frac{\pi}{4}$ to find the slope of the function:

$$\begin{aligned} \frac{dy}{dx} &= \frac{\frac{dy}{d\theta}}{\frac{dx}{d\theta}} \\ &= \frac{2\sin(4\theta)\sin\theta + \cos\theta\sin^2(2\theta)}{2\sin(4\theta)\cos\theta - \sin\theta\sin^2(2\theta)} \\ &= -1 \end{aligned}$$

The next two things needed to complete the line equation are x_1 and y_1. This is just

evaluating x and y at $\theta = \frac{\pi}{4}$.

$$\begin{aligned} y_1 &= \sin^2(2\theta)\sin\theta \\ &= \frac{\sqrt{2}}{2} \end{aligned}$$

$$\begin{aligned} x_1 &= \sin^2(2\theta)\cos\theta \\ &= \frac{\sqrt{2}}{2} \end{aligned}$$

Plugging everything in to the line equation to get the final answer:

$$\begin{aligned} y - y_1 &= m(x - x_1) \\ y - \frac{\sqrt{2}}{2} &= -\left(x - \frac{\sqrt{2}}{2}\right) \end{aligned}$$

9.6 Areas of Regions Bound by Polar Curves

9.6.1 Area Bound by a Single Polar Curve

The area bound by a polar curve r in the interval $[a, b]$ is equal to:

$$\int_a^b \frac{1}{2} r^2 \, d\theta.$$

To get to this formula, imagine the area split up into an infinite amount of "pie sections" of radius r (where the function is at that point), and of angle $d\theta$ (an infinitely small angle). The area of each one of these sections would be equal to:

$$\begin{aligned} A &= \underbrace{\frac{d\theta}{2\pi}}_{\text{Fraction of } 2\pi} \cdot \underbrace{\pi r^2}_{\text{Area of a circle}} \\ &= \frac{1}{2} r^2 \, d\theta \end{aligned}$$

The sum of all of these sections could be found using integrals, thus the above formula.

9.6.2 Area Bound by Two Polar Curves

The steps in finding the area bound by polar curves is very similar to that of normal functions. First, draw out the curves to see which one is on the outside, or further away from the origin. Given two polar curves $f(\theta) \geq g(\theta) \, \forall \, \theta \in [a, b]$, then the area bound by the two curves is equal to:

$$\frac{1}{2} \int_a^b (f(\theta))^2 - (g(\theta))^2 \, d\theta.$$

Examples:

1.

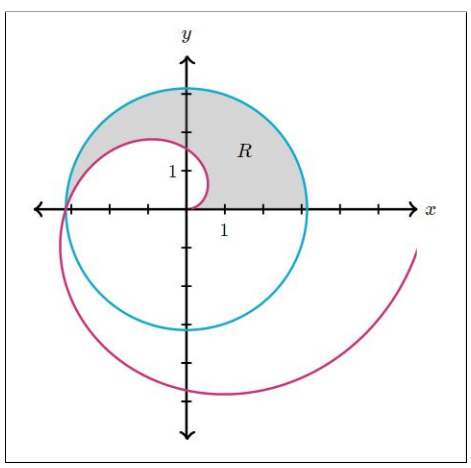

Figure 26: Area between $r = \pi$ and $r = \theta$ in quadrant 2 (source)

What is the area between the two polar curves $r = \pi$ and $r = \theta$ in the first two quadrants?

   First graphing the area, we see that $\pi \geq \theta$ within the first two quadrants, that is, between 0 and π (Figure 24).

Therefore the area of this region is equal to:

$$\frac{1}{2} \int_0^\pi \left(\pi^2 - \theta^2\right) \, d\theta.$$

2.

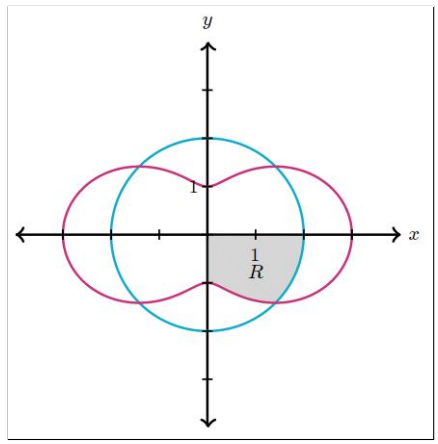

Figure 27: Area between $r = 2$ and $r = 2 + \cos(2\theta)$ in quadrant 4 (source)

What is the area between the two polar curves $r = 2$ and $r = 2 + \cos(2\theta)$ in the fourth quadrant? The two graphs intersect at $\theta = -\frac{\pi}{4}$.

   First graphing the area, we see that it's not the case where one curve is always greater than the other (Figure 25).

In order to solve for this area, we can split it up into two sections, one from $-\frac{\pi}{2}$ to $-\frac{\pi}{4}$, and the other from $-\frac{\pi}{4}$ to 0. Notice that the two areas split at where the two graphs intersect.

The first section (from $-\frac{\pi}{2}$ to $-\frac{\pi}{4}$) is just the area under $r = 2+\cos(2\theta)$. Therefore its area is:

$$\frac{1}{2}\int_{-\frac{\pi}{2}}^{-\frac{\pi}{4}} (2 + \cos(2\theta))^2 \, d\theta.$$

The second section (from $-\frac{\pi}{4}$ to 0) is just the area under $r = 2$. Therefore its area is:

$$\frac{1}{2}\int_{-\frac{\pi}{4}}^{0} 4 \, d\theta.$$

Combining the two areas we get that the total area bound by the two curves is equal to:

$$\frac{1}{2}\int_{-\frac{\pi}{2}}^{-\frac{\pi}{4}} (2+\cos(2\theta))^2 \, d\theta + \frac{1}{2}\int_{-\frac{\pi}{4}}^{0} 4 \, d\theta.$$

10 Infinite Sequences and Series

An infinite series is the sum of an infinite number of terms in a sequence.

10.1 Convergence and Divergence of Infinite Series

An infinite series **converges** if $\lim_{n\to\infty} a_n$ approaches a value that is not $\pm\infty$. Otherwise it diverges.

10.1.1 Partial Sums

A partial sum is the sum of the first n terms of an infinite series. It is usually represented as S_n. For example,

$$\begin{aligned}
S_1 &= \sum_{n=1}^{1} a_n = a_1 \\
S_2 &= \sum_{n=1}^{2} a_n = a_1 + a_2 \\
S_3 &= \sum_{n=1}^{3} a_n = a_1 + a_2 + a_3 \\
&\vdots \\
S &= \sum_{n=1}^{\infty} a_n = a_1 + a_2 + a_3 + \cdots
\end{aligned}$$

Partial sums can also be used to evaluate a term in the series.

$$a_n = S_n - S_{n-1}.$$

For example, the nth partial sum of the series a is:

$$S_n = 2 - \frac{4}{n^2}.$$

What is a_5?

To solve this, remember what a partial sum really is.

$$\underbrace{\overbrace{a_1 + a_2 + a_3 + a_4}^{S_4} + a_5}_{S_5}$$

Therefore,

$$\begin{aligned} a_5 &= S_5 - S_4 \\ &= 2 - \frac{4}{5^2} - \left(2 - \frac{4}{4^2}\right) \\ a_5 &= \frac{9}{100} \end{aligned}$$

The sum of the entire sequence a_n is equal to S. The formula to find S is:

$$S = \lim_{n\to\infty} S_n.$$

For example, given

$$S_n = 6n + \frac{1}{n^3}$$

what is S?

$$\begin{aligned} S &= \lim_{n\to\infty} S_n \\ &= \lim_{n\to\infty} 6n + \frac{1}{n^3} \\ &= \infty \end{aligned}$$

Therefore S is equal to infinity and it diverges.

10.2 Types of Series

10.2.1 Arithmetic Series

Arithmetic series are where each term is derived from the previous term by adding or subtracting a constant. (E.g. $1, 3, 5, 7, 9, \cdots$)

$$\sum_{n=1}^{\infty}(a_1 + d(n-1))$$

Convergent: never

Divergent: always

10.2.2 Geometric Series

Geometric series are where each term is derived from the previous term by multiplying or dividing a constant. (E.g. $1, 2, 4, 8, 16, \cdots$)

$$\sum_{n=1}^{\infty} a_1 r^{n-1}$$

Convergent: $|r| < 1$ with $S = \frac{a_1}{1-r}$ (sum of infinite geometric series)

Divergent: $|r| \geq 1$

10.2.3 P-Series

A p-series is a special type of geometric series. Their general form can be written as (p is constant):

$$\sum_{n=1}^{\infty} \frac{1}{n^p}$$

Convergent: $p > 1$

Divergent: $0 < p \leq 1$

10.2.4 Harmonic Series

The harmonic series is a specific p-series where $p = 1$.

$$\sum_{n=1}^{\infty} \frac{1}{n}$$

Convergent: never

Divergent: always

10.3 Convergence and Divergence Tests

10.3.1 Divergence Test

If $\lim_{n\to\infty} a_n \neq 0$ then $\sum_{n=1}^{\infty} a_n$ diverges.

10.3.2 Integral Test for Convergence

Given $f(x)$ is a <u>positive and decreasing</u> function over the interval $[k, \infty)$, such that $f(n) = a_n$, then:

If $\int_k^{\infty} f(x)\,dx$ converges so does $\sum_{n=k}^{\infty} a_n$.

If $\int_k^{\infty} f(x)\,dx$ diverges so does $\sum_{n=k}^{\infty} a_n$.

10.3.3 Comparisson Test

Given two series $\sum a_n$ and $\sum b_n$ such that a_n, $b_n \geq 0$ for all n and $a_n \geq b_n$ for all n, then:

If $\sum a_n$ converges so does $\sum b_n$.

If $\sum b_n$ diverges so does $\sum a_n$.

(If the lower one diverges the upper one can't converge, and if the upper one converges the lower one can't diverge.)

10.3.4 Alternating Series Test

Given a series $\sum a_n$ and either $a_n = (-1)^n b_n$ or $a_n = (-1)^{n+1} b_n$ where $b_n \geq 0$ for all n. Then if:

$$\lim_{n\to\infty} b_n = 0 \quad \text{and} \quad \{b_n\} \text{ is a decreasing sequence}$$

then $\sum a_n$ converges.

10.3.5 Ratio Test

Given a series $\sum a_n$, let

$$L = \lim_{n\to\infty} \left| \frac{a_{n+1}}{a_n} \right|.$$

If $L < 1$ the series converges absolutely.

If $L > 1$ the series diverges.

If $L = 1$ the test is inconclusive.

10.3.6 Absolute vs Conditional Convergence

A series $\sum a_n$ is **absolutely convergent** if $\sum |a_n|$ is convergent.

If $\sum a_n$ is convergent and $\sum |a_n|$ is divergent than it is **conditionally convergent**.

10.4 Power Series

A power series is any series that can be written in the form of:

$$\sum_{n=0}^{\infty} a_n(x-c)^n.$$

where a_n and c are numbers. The power series can be written as a function of x.

An example of a power series is:

$$\sum_{n=1}^{\infty} \frac{(-1)^n n}{4^n}(x+3)^n.$$

10.4.1 Radius and Interval of Convergence

If a power series converges such that

$$|x-c| < R$$

then R is called the **radius of convergence**. The **interval of convergence** is just the radius of convergence rewritten as an interval.

$$c - R < x < c + R$$

To determine that radius or interval of convergence for a power series, simply use any one of the convergence tests. The ratio test is usually very effective.

Examples:

1. Find the radius and interval of convergence for the following power series:

$$\sum_{n=1}^{\infty} \frac{(-1)^n n}{4^n}(x+3)^n.$$

The ratio test is one way to solve this. The series will converge if:

$$\lim_{n\to\infty} \left| \frac{a_{n+1}}{a_n} \right| < 1.$$

Plugging in the given series:

$$\lim_{n\to\infty}\left|\frac{(-1)^{n+1}(n+1)(x+3)^{n+1}}{4^{n+1}}\cdot\frac{4^n}{(-1)^n(n)(n+3^n)}\right|<1$$

$$\lim_{n\to\infty}\left|\frac{-(n+1)(x+3)}{4n}\right|<1$$

Keep in mind that x is not actually part of the limit, so it can be written on the outside of the limit.

$$|x+3|\cdot\lim_{n\to\infty}\frac{n+1}{4n}<1$$

$$\frac{1}{4}|x+3|<1$$

$$|x+3|<4$$

Therefore the radius of convergence for the power series is $|x+3|<4$. Now to find the interval of convergence:

$$|x+3|<4$$

$$-4<x+3<4$$

$$-7<x<1.$$

The final step is to see if either of the endpoints will cause the series to converge. First testing out $x=1$:

$$\sum_{n=1}^{\infty}\frac{(-1)^n n}{4^n}(1+3)^n$$

$$\sum_{n=1}^{\infty}(-1)^n n$$

By the alternating series test this series diverges.

Next testing out $x = -7$:

$$\sum_{n=1}^{\infty} \frac{(-1)^n n}{4^n}(-7+3)^n$$

$$\sum_{n=1}^{\infty}(-1)^{n+1}n$$

By the alternating series test this series also diverges.

It can thus be concluded that the interval of convergence for the original series is $-7 < x < 1$.

2. Find the radius and interval of convergence for the following power series:

$$\sum_{n=1}^{\infty} \frac{4(x-5)^n}{n^2(-4)^n}.$$

The ratio test can be used to solve this. The series converges if:

$$\lim_{n\to\infty} \left| \frac{a_{n+1}}{a_n} \right| < 1.$$

Plugging in the given series and solving:

$$\lim_{n\to\infty} \left| \frac{4(x-5)^{n+1}}{(n+1)^2(-4)^{n+1}} \cdot \frac{n^2(-4)^n}{4(x-5)^n} \right| < 1$$

$$\lim_{n\to\infty} \left(\frac{n^2}{4(n+1)^2} \right) \cdot |x-5| < 1$$

$$\frac{|x-5|}{4} < 1$$

$$|x-5| < 4$$

$$1 < x < 9$$

Now to check if either if the series converges at either of the endpoints. First testing out $x = 9$:

$$\sum_{n=1}^{\infty} \frac{4(9-5)^n}{n^2(-4)^n}$$

$$\sum_{n=1}^{\infty} \frac{4}{n^2} \cdot (-1)^{n+1}$$

By the alternating series test this series converges.

Next testing $x = 1$:

$$\sum_{n=1}^{\infty} \frac{4(1-5)^n}{n^2(-4)^n}$$

$$\sum_{n=1}^{\infty} \frac{4}{n^2} \cdot (-1)^n$$

By the alternating series test this series also converges.

Therefore the interval of convergence for the original series is $1 \leq x \leq 9$.

10.5 Taylor and Maclaurin Series

The **Taylor Series** centered at c of $f(x)$:

$$\begin{aligned} f(x) &= \sum_{n=0}^{\infty} \frac{f^{(n)}(c)}{n!}(x-c)^n \\ &= f(c) + f'(c)(x-c) + \frac{f''(c)(x-c)^2}{2!} + \frac{f'''(c)(x-c)^3}{3!} + \cdots \end{aligned}$$

The nth degree Taylor polynomial of $f(x)$ is:

$$T_n(x) = \sum i = 0^n \frac{f^{(i)}(c)}{i!}(x-c)^i.$$

The **Maclaurin Series** is just the Taylor Series centered at 0:

$$\begin{aligned} f(x) &= \sum_{n=0}^{\infty} \frac{f^{(n)}(0)}{n!}x^n \\ &= f(0) + f'(0)x + \frac{f''(0)x^2}{2!} + \frac{f'''(0)x^3}{3!} + \cdots \end{aligned}$$

10.5.1 Lagrange Error Bound

The error of a Taylor polynomial is equal to:

$$R_n = f(x) - T_n(x).$$

The Lagrange Error Bound for $R_n(x)$, the error of approximating $f(x)$ with the nth Taylor polynomial of f about c is:

$$|R_n(x)| \leq \left| \frac{M}{(n+1)!}(x-c)^{n+1} \right|.$$

Where M is the maximum value of $f^{(n+1)}(z)$ for any value z between x and c.

Examples:

1. Estimating $\sin(-0.1)$ using a Maclaurin polynomial, what is the least degree of polynomial that assures an error smaller than 0.001?

   The absolute value for the $(n+1)^{\text{th}}$ derivative of $\sin(x)$ is never more than 1. Its derivatives go through the cycle:

   $$\sin(x)$$
   $$\cos(x)$$
   $$-\sin(x)$$
   $$-\cos(x)$$

   We can now plug in what we know into the Lagrange Error Bound. Note that $c = 0$ because this is a Maclaurin Series.

   $$\begin{aligned} |R_n(-0.1)| &\leq \left| \frac{1}{(n+1)!}(-0.1)^{n+1} \right| \\ &= \frac{(-0.1)^{n+1}}{(n+1)!} \end{aligned}$$

   The inequality to satisfy is:

   $$\frac{(-0.1)^{n+1}}{(n+1)!} < 0.001$$

   Through trial and error we find that the smallest possible n is 2.

   Therefore the least degree polynomial that assures an error smaller than 0.001 is $n = 2$.

2. Estimating $\ln(1.7)$ using a Taylor polynomial about $x = 2$, what is the least degree of the polynomial that assures an error smaller than 0.001?

   (The nth derivative of $\ln(x)$ for all $n \geq 1$ is:)

$$(-1)^{n+1}\frac{(n-1)!}{x^n}.$$

   The maximum value for the $(n+1)^{\text{th}}$ derivative of $\ln(x)$ is:

$$\frac{n!}{x^{n+1}}.$$

   Where x is between 1.7 and 2. It can be proven that $x = 1.7$ would yield a greater result.

   Plugging in everything into the Lagrange Error Bound:

$$\begin{aligned} |R_n(1.7) &\leq \left| \frac{n!}{1.7^{n+1}} \cdot \frac{1}{(n+1)!} \cdot (1.7-2)^{n+1} \right| \\ &= \frac{(0.3)^{n+1}}{(1.7)^n(n+1)} \end{aligned}$$

   The inequality to satisfy is:

$$\frac{(0.3)^{n+1}}{(1.7)^n(n+1)} < 0.001$$

   Through trial and error we find that the smallest possible n is 3.

   Therefore the least degree polynomial that assures an error less than 0.001 is $n = 3$.

10.5.2 Important Maclaurin Series

Some important Maclaurin Series that may be useful in solving problems:

$$e^x = \sum_{n=0}^{\infty} \frac{x^n}{n!} = 1 + x + \frac{x^2}{2!} + \frac{x^3}{3!} + \cdots$$

$$\cos(x) = \sum_{n=0}^{\infty} \frac{(-1)^n x^{2n}}{(2n)!} = 1 - \frac{x^2}{2!} + \frac{x^4}{4!} - \frac{x^6}{6!} + \cdots$$

$$\sin(x) = \sum_{n=0}^{\infty} \frac{(-1)^n x^{2n+1}}{(2n+1)!} = x - \frac{x^3}{3!} + \frac{x^5}{5!} - \frac{x^7}{7!} + \cdots$$

10.5.3 Function as a Geometric Sequence

Note that the sum of an infinite geometric sequence is:

$$\frac{a}{1-r}$$

Where a is the first term and r is the common ratio.

So if a function follows roughly the same structure it can be rewritten as a geometric sequence. For example,

$$f(x) = \frac{1}{3+x^2}$$

resembles the sum of a geometric sequence. We can rearrange it to have it closer resemble the sum.

$$\begin{aligned} f(x) &= \frac{1}{3+x^2} \\ &= \frac{\frac{1}{3}}{1+\frac{x^2}{3}} \end{aligned}$$

Therefore the first term is $\frac{1}{3}$ and the common ratio is $-\frac{x^2}{3}$. The series can thus be written as:

$$\frac{1}{3} - \frac{x^2}{9} + \frac{x^4}{27} + \cdots .$$

10.6 Error Bounds of Convergent Infinite Series

10.6.1 Alternating Series Error Bound

An alternating series can be approximated by finding the sum of its first k elements. The sum of the remaining terms will be the **remainder**.

$$\sum_{n=1}^{\infty} a_n = \sum_{n=1}^{k} a_n + \sum_{n=k+1}^{\infty} a_n$$

$$S = \underbrace{S_k}_{\text{approximation}} + \underbrace{\sum_{n=k+1}^{\infty} a_n}_{\text{remainder}}$$

The remainder for the sum of the first k elements is usually written as R_k.

$$R_k = a_{k+1} + a_{k+2} + a_{k+3} + \cdots$$
$$S = S_k + R_k$$

Because a is an alternating series, R_k can be either positive or negative. The sign of R_k is equal to the sign of $a_{k+1} + a_{k+2}$. If R_k is positive, then the approximation is an <u>underestimate</u> of S. Otherwise the approximation is an <u>overestimate</u> of S.

Another relation between the remainder and the series is:

$$|R_k| \leq |a_{k+1}| \leq |\text{error}|.$$

('error' is explained in the example below)

Example:

$$\sum_{n=1}^{\infty} \frac{(-1)^{n+1}}{n^4}$$

Using the alternate series test, what is the least number of terms necessary to approx-

imate the series to within ± 0.0001 of the actual value?

$$|a_{k+1}| \leq |\text{error}|$$

$$\left|\frac{(-1^{k+2})}{(k+1)^4}\right| \leq |\pm 0.0001|$$

$$\frac{1}{(k+1)^4} \leq 0.0001$$

$$10000 \leq (k+1)^4$$

$$k+1 \geq 10$$

$$k \geq 9$$

Therefore the least number of terms necessary to approximate the series to within ± 0.0001 of the actual value is 9.