You must show **all** your work! Answers without supporting work will not be given credit.

All problems are inspired by our *Introduction to Logic Design* **3rd** *Edition* text.

Only neatly hand-written or typed work will be accepted.

Homework must be in PDF format and should be scanned using, at minimum, a phone camera scanning app.

This homework is worth 10 points.

Name: Idanna Collins

1.

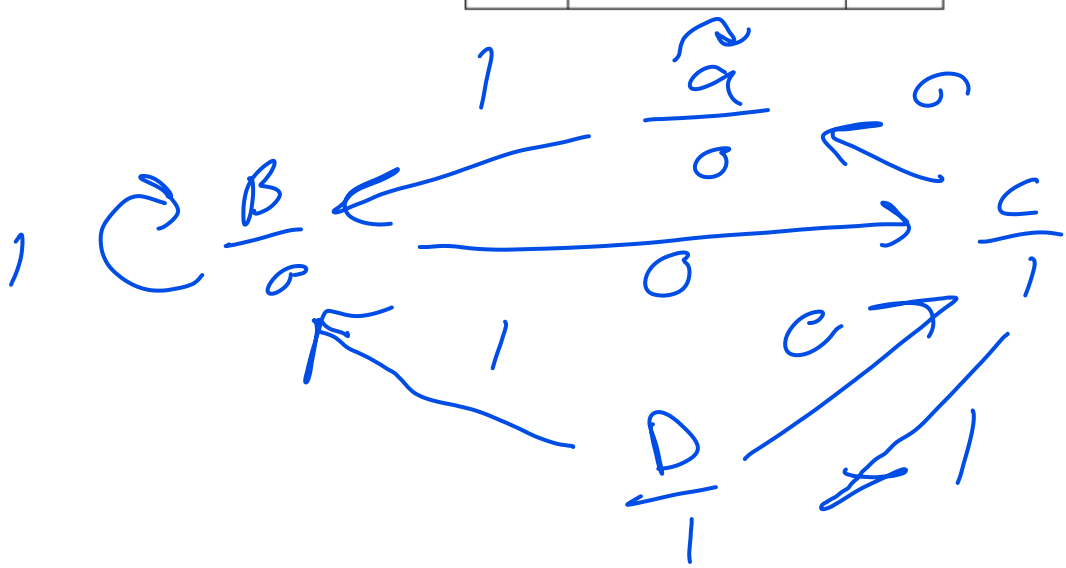

Draw both the state diagram and complete the timing sequence as x changes until you have no distinct state information remaining. (1 Point)

| $q$ | $q^*$ $x=0$ | $q^*$ $x=1$ | $z$ |
|---|---|---|---|
| A | A | B | 0 |
| B | C | B | 0 |
| C | A | D | 0 |
| D | C | B | 1 |

| $x$ | 0 | 0 | 1 | 1 | 0 | 1 | | ? |
|---|---|---|---|---|---|---|---|---|
| $q$ | ? | ? | A | B | B | C | D | ? ? |
| $z$ | ? | 0 | 0 | 0 | 0 | 0 | 1 | 0 ? |

2.

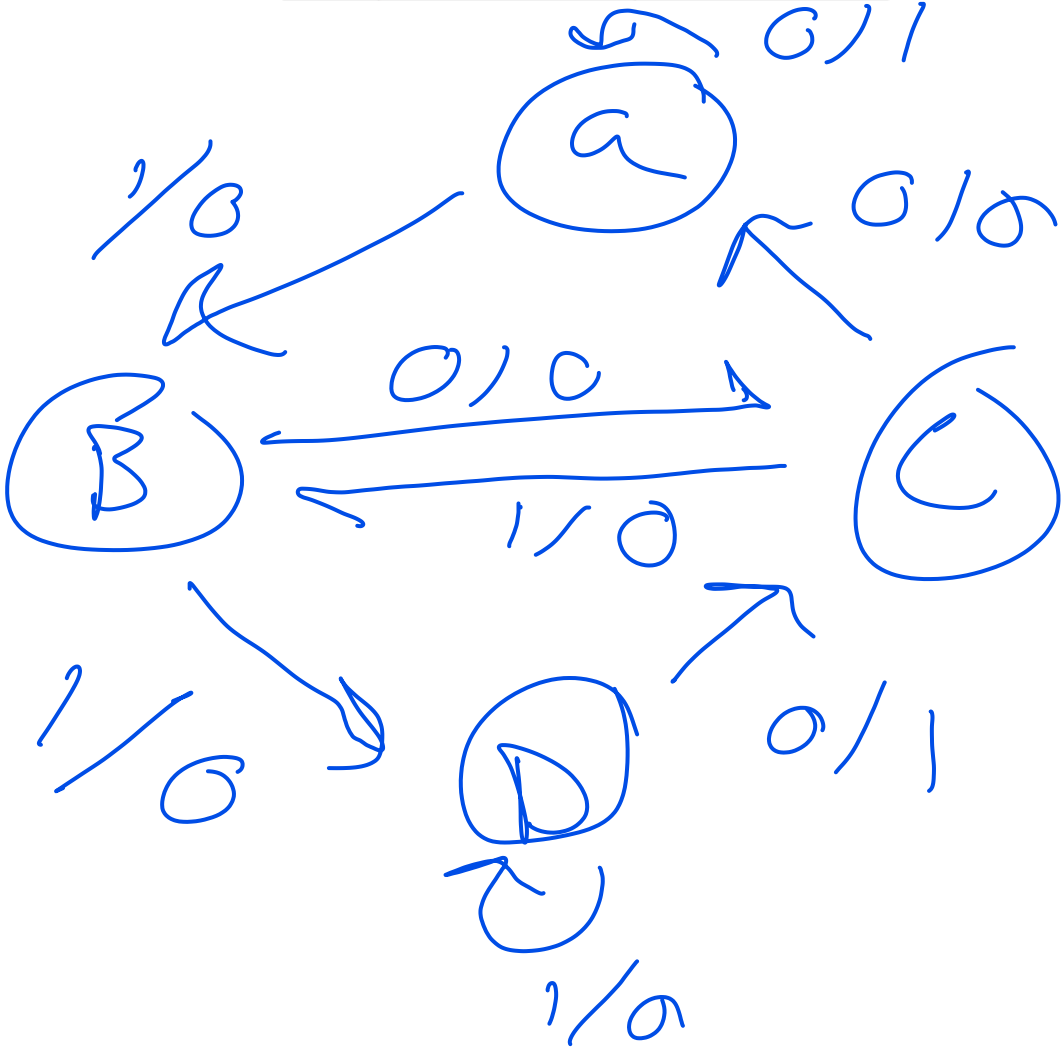

Draw both the state diagram and complete the timing sequence as x changes until you have no distinct state information remaining. (1 Point)

| $q$ | $q^*$ $x=0$ | $q^*$ $x=1$ | $z$ $x=0$ | $z$ $x=1$ |
|---|---|---|---|---|
| A | A | B | 1 | 0 |
| B | C | D | 0 | 0 |
| C | A | B | 0 | 0 |
| D | C | D | 1 | 0 |

| $x$ | 1 | 0 | 1 | 1 | 1 | 0 | ? | ? |
|---|---|---|---|---|---|---|---|---|
| $q$ | ? | ? | C | B | D | C | 0 | ? |
| $z$ | 0 | ? | 0 | 0 | 0 | 1 | 0 | ? |

3.

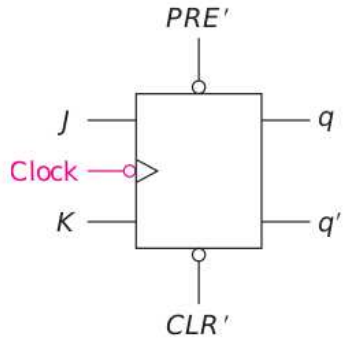

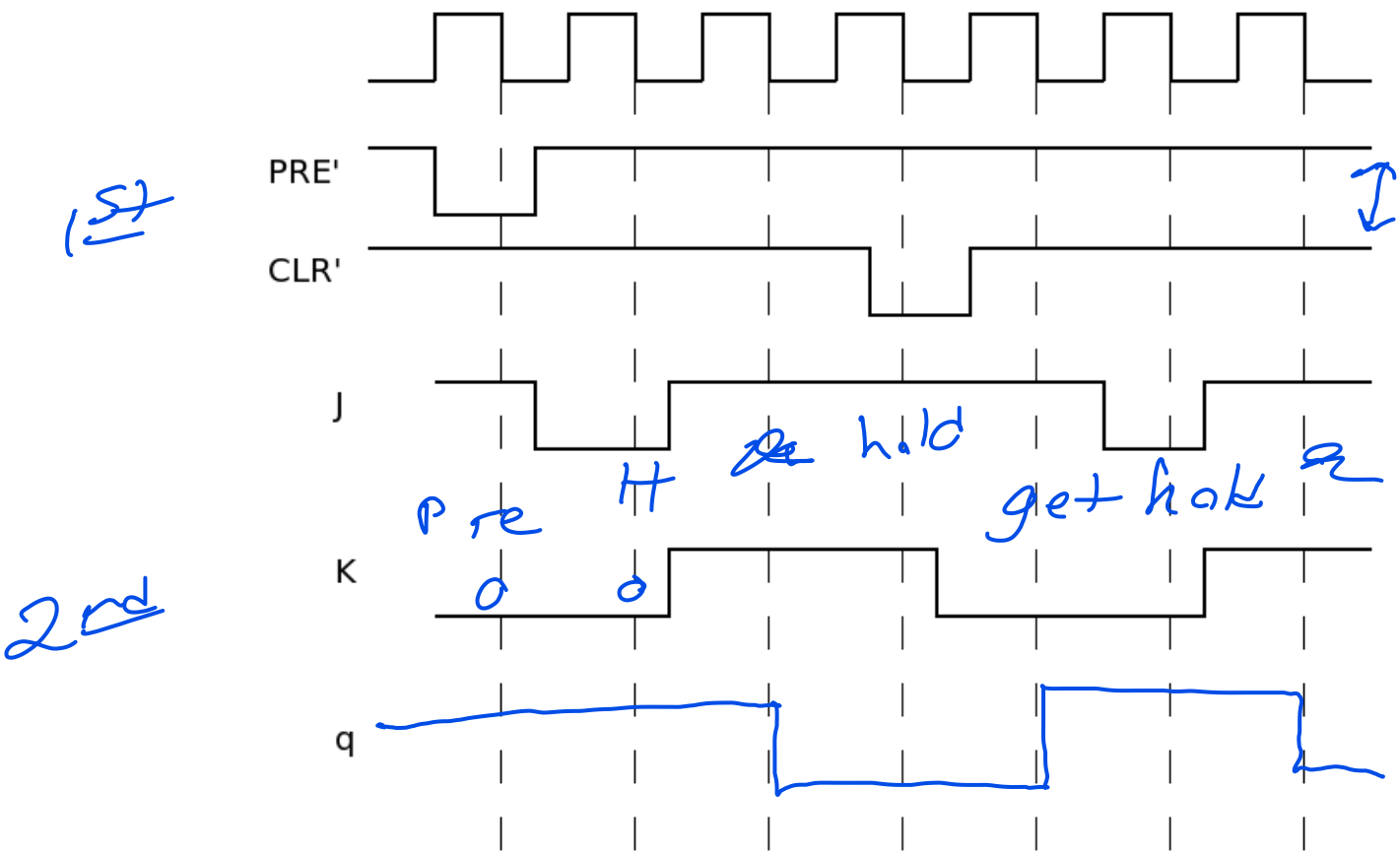

Given the following JK flip-flop,

Complete the timing diagram; show the states of **q** in a timing diagram. Remember to take the CLR' signal into consideration. Number the clock edges (starting from 1 and then 2, 3, . . . ) and state the JK's action (HOLD, RESET, SET, or TOGGLE) at each clock edge. (2 Points)

4.

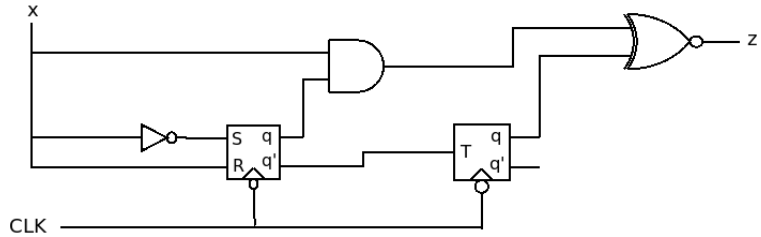

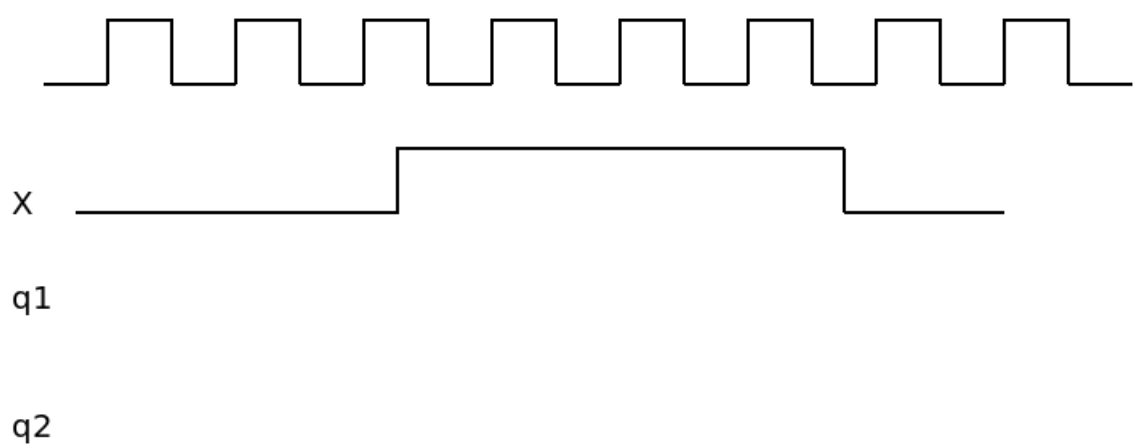

Given the following sequential circuit, give the equations for $q_1^*$ and $q_2^*$ (give the unsimplified SoP version for your answer, simplify for yourself as needed), construct the state tables, and use the graphic to complete a timing trace; notice, these are trailing edge flip flops. Assume the circuit begins in $q_1 q_2 = 00$ and continue your trace as long as the clock is shown, i.e. you will have one "?" as the clock ticks down and $x$ is not given. Note: the last gate is an XNOR gate. (3 Points)

.

$q_1^* =$ $x'x'q'_1 + x'$

$q_2^* =$ $q'_1 q_2 + q_1 q_2 = (q_1 \oplus q_2)^2$

| $q_1$ | $q_2$ | $q_1^* q_2^*$ $x=0$ | $q_1^* q_2^*$ $x=1$ | $z$ $x=0$ | $z$ $x=1$ |
|---|---|---|---|---|---|
| 0 | 0 | 11 | 01 | 1 | 1 |
| 0 | 1 | 10 | 00 | 0 | 1 |
| 1 | 0 | 10 | 00 | 1 | 0 |
| 1 | 1 | 11 | 01 | 0 | 1 |

5.

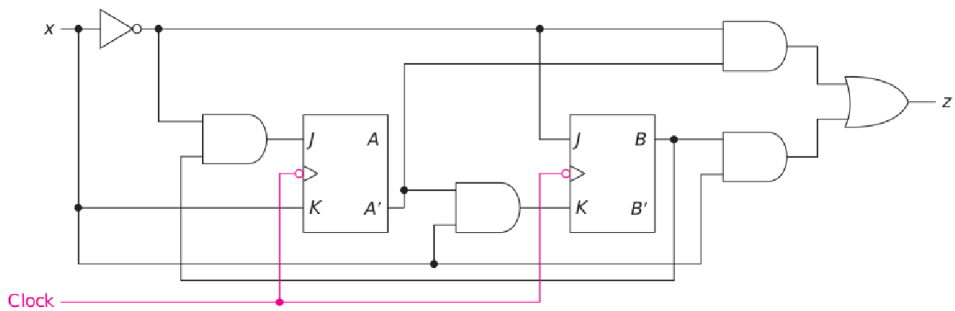

Given the following sequential circuit, provide equations for $A^*$ and $B^*$ (give the unsimplified SoP version for your answer, simplify for yourself as needed), construct a state table, and complete the timing trace until no state information remains. (3 Points)

.

$A^* =$ $\sigma(A+B)$

$B^* =$ $(x'x)(x+B)$

| $A$ | $B$ | $A^*B^*$ $x=0$ | $A^*B^*$ $x=1$ | $z$ $x=0$ | $z$ $x=1$ |
|---|---|---|---|---|---|
| 0 | 0 | 01 | 00 | 1 | 0 |
| 0 | 1 | 11 | 00 | 1 | 1 |
| 0 | 0 | 11 | 00 | 0 | 0 |
| 0 | 1 | 01 | 00 | 0 | 1 |

| $x$ | 0 | 0 | 1 | 1 | 0 | 0 | 1 | 1 | 0 | ? | ? | ? |
|---|---|---|---|---|---|---|---|---|---|---|---|---|
| $A$ | 1 | 1 | 0 | 0 | 0 | 0 | 1 | 0 | 0 | 0 | ? | ? |
| $B$ | ? | 1 | 1 | 0 | 0 | 1 | 1 | 1 | 0 | 1 | ? | ? |
| $z$ | 0 | 0 | 1 | 1 | 1 | 1 | 1 | 1 | 1 | 1 | ? | ? |

The End.