Geometry 9 ____ Name _____

Prof. Fernando D. Cruz Asig 25B

8.1 Geometric Mean and Pythagorean Theorem

Date_____ Period____

Find the missing length indicated. Leave your answer in simplest radical form.

1)

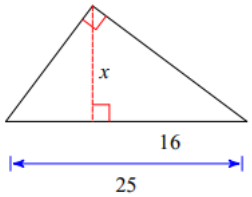

2)

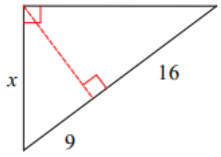

3)

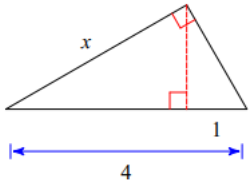

4)

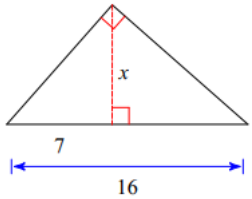

5)

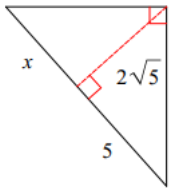

6)

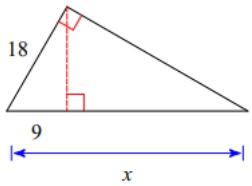

7)

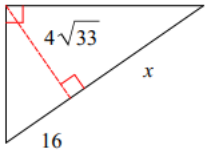

8)

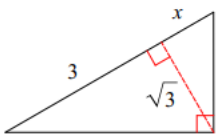

9)

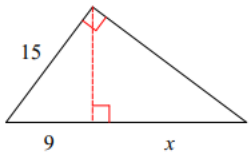

10)

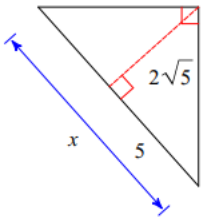

11)

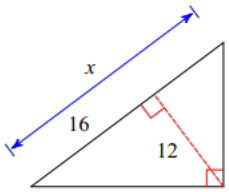

12)

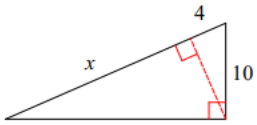

State if each triangle is a right triangle.

13)

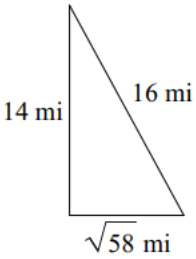

14)

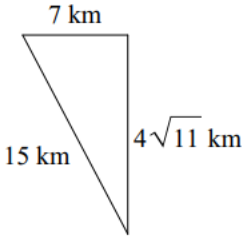

15)

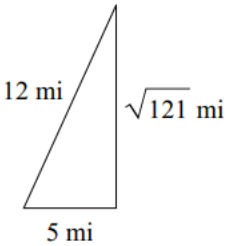

16)

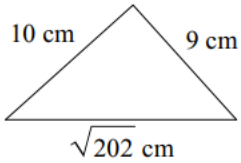

Find the missing side of each triangle. Leave your answers in simplest radical form.

17)

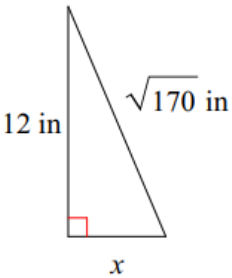

18)

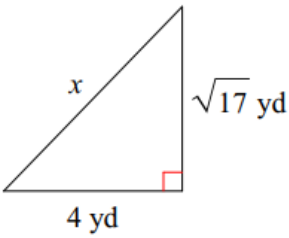

19)

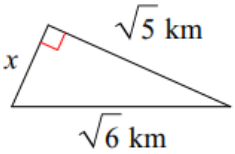

20)

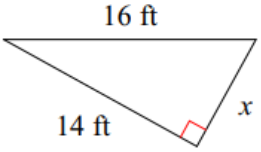