Monthly Test

1. Simplify: $\sqrt{18} \times 2\sqrt{50} \times \sqrt{20}$ [2]
2. If CP = Rs 2000, P% = 20%. find P and S.P [2]
3. Draw net diagram of Cone [2]
4. Draw 45 angle with Compass [2]
5. what is complement angle? Draw an example [2]
6. There are 100 students in examination. Girls are 40. (i) find the ratio of girls and total student [3]
   (ii) find the ratio of boys and total student
   (iii) find the ratio of boys and girls.
7. Simplify: $(x^2)^{a-b} \times (x^2)^{b-c} \times (x^2)^{c-a}$ [2]
8. If A = {vowel letters}. find the cardinal number of A [2]
9.

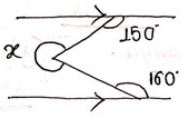

find the Value of x. [2]

Monthly Test

1. Simplify: $\sqrt{18} \times 2\sqrt{50} \times \sqrt{20}$ [2]
2. If CP = Rs 2000, P% = 20%. find P and S.P [2]
3. Draw net diagram of Cone [2]
4. Draw 45 angle with Compass [2]
5. what is complement angle? Draw an example [2]
6. There are 100 students in examination. Girls are 40. (i) find the ratio of girls and total student [3]
   (ii) find the ratio of boys and total student
   (iii) find the ratio of boys and girls.
7. Simplify: $(x^2)^{a-b} \times (x^2)^{b-c} \times (x^2)^{c-a}$ [2]
8. If A = {vowel letters}. find the cardinal number of A [2]
9.

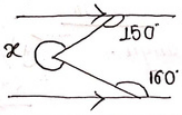

find the Value of x. [2]

Monthly Test

1. Simplify: $\sqrt{18} \times 2\sqrt{50} \times \sqrt{20}$ [2]
2. If CP = Rs 2000, P% = 20%. find P and S.P [2]
3. Draw net diagram of Cone [2]
4. Draw 45 angle with Compass [2]
5. what is complement angle? Draw an example [2]
6. There are 100 students in examination. Girls are 40. (i) find the ratio of girls and total student [3]
   (ii) find the ratio of boys and total student
   (iii) find the ratio of boys and girls.
7. Simplify: $(x^2)^{a-b} \times (x^2)^{b-c} \times (x^2)^{c-a}$ [2]
8. If A = {vowel letters}. find the cardinal number of A [2]
9.

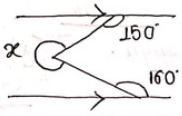

find the Value of x. [2]

Monthly Test

1. Simplify: $\sqrt{18} \times 2\sqrt{50} \times \sqrt{20}$ [2]
2. If CP = Rs 2000, P% = 20%. find P and S.P [2]
3. Draw net diagram of Cone [2]
4. Draw 45 angle with Compass [2]
5. what is complement angle? Draw an example [2]
6. There are 100 students in examination. Girls are 40. (i) find the ratio of girls and total student [3]
   (ii) find the ratio of boys and total student
   (iii) find the ratio of boys and girls.
7. Simplify: $(x^2)^{a-b} \times (x^2)^{b-c} \times (x^2)^{c-a}$ [2]
8. If A = {vowel letters}. find the cardinal number of A [2]
9.

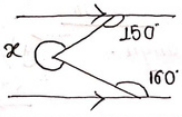

find the Value of x. [2]

Monthly Test

1. Simplify: $\sqrt{18} \times 2\sqrt{50} \times \sqrt{20}$ [2]
2. If CP = Rs 2000, P% = 20%. find P and S.P [2]
3. Draw net diagram of Cone [2]
4. Draw 45 angle with Compass [2]
5. what is complement angle? Draw an example [2]
6. There are 100 students in examination. Girls are 40. (i) find the ratio of girls and total student [3]
   (ii) find the ratio of boys and total student
   (iii) find the ratio of boys and girls.
7. Simplify: $(x^2)^{a-b} \times (x^2)^{b-c} \times (x^2)^{c-a}$ [2]
8. If A = {vowel letters}. find the cardinal number of A [2]
9. find the Value of x. [2]

Monthly Test

1. Simplify: $\sqrt{18} \times 2\sqrt{50} \times \sqrt{20}$ [2]
2. If CP = Rs 2000, P% = 20%. find P and S.P [2]
3. Draw net diagram of Cone [2]
4. Draw 45 angle with Compass [2]
5. what is complement angle? Draw an example [2]
6. There are 100 students in examination. Girls are 40. (i) find the ratio of girls and total student [3]
   (ii) find the ratio of boys and total student
   (iii) find the ratio of boys and girls.
7. Simplify: $(x^2)^{a-b} \times (x^2)^{b-c} \times (x^2)^{c-a}$ [2]
8. If A = {vowel letters}. find the cardinal number of A [2]
9.

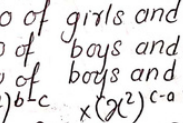

find the Value of x. [2]

Monthly Test

1. Simplify: $\sqrt{18} \times 2\sqrt{50} \times \sqrt{20}$ [2]
2. If CP = Rs 2000, P% = 20%. find P and S.P [2]
3. Draw net diagram of Cone [2]
4. Draw 45 angle with Compass [2]
5. what is complement angle? Draw an example [2]
6. There are 100 students in examination. Girls are 40. (i) find the ratio of girls and total student [3]
   (ii) find the ratio of boys and total student
   (iii) find the ratio of boys and girls.
7. Simplify: $(x^2)^{a-b} \times (x^2)^{b-c} \times (x^2)^{c-a}$ [2]
8. If A = {vowel letters}. find the cardinal number of A [2]
9.

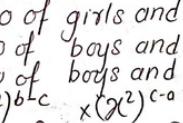

find the Value of x. [2]

Monthly Test

1. Simplify: $\sqrt{18} \times 2\sqrt{50} \times \sqrt{20}$ [2]
2. If CP = Rs 2000, P% = 20%. find P and S.P [2]
3. Draw net diagram of Cone [2]
4. Draw 45 angle with Compass [2]
5. what is complement angle? Draw an example [2]
6. There are 100 students in examination. Girls are 40. (i) find the ratio of girls and total student [3]
   (ii) find the ratio of boys and total student
   (iii) find the ratio of boys and girls.
7. Simplify: $(x^2)^{a-b} \times (x^2)^{b-c} \times (x^2)^{c-a}$ [2]
8. If A = {vowel letters}. find the cardinal number of A [2]
9.

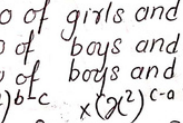

find the Value of x. [2]

Monthly Test

1. Simplify: $\sqrt{18} \times 2\sqrt{50} \times \sqrt{20}$ [2]
2. If CP = Rs 2000, P% = 20%. find P and S.P [2]
3. Draw net diagram of Cone [2]
4. Draw 45 angle with Compass [2]
5. what is complement angle? Draw an example [2]
6. There are 100 students in examination. Girls are 40. (i) find the ratio of girls and total student [3]
   (ii) find the ratio of boys and total student
   (iii) find the ratio of boys and girls.
7. Simplify: $(x^2)^{a-b} \times (x^2)^{b-c} \times (x^2)^{c-a}$ [2]
8. If A = {vowel letters}. find the cardinal number of A [2]
9. find the Value of x. [2]