Danielle Medeiros Amaral - CTI/317

Quadriláteros

1. 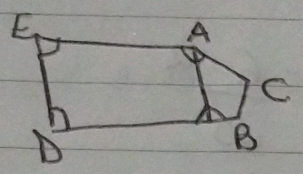

$90° - 60° = 30°$

resposta letra D

2. 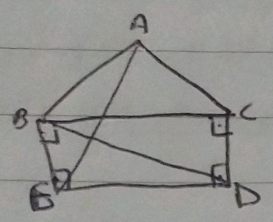

$45 + 45 = 90$ $90 - 180 = 90$

$30 + 45 = 75°$

$180° - 75° = 105$

$30 \quad 90 = 90F = 1350 \quad F = 15$

$F \quad 45 \qquad 105 + 15 = 120$ resposta letra C

3. 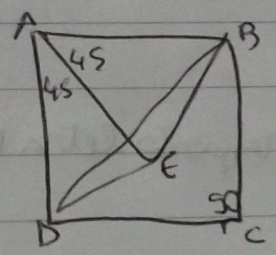

$45 + 30 = 75$

$75 + 75 = 150$

$180 - 150 = 30$ resposta letra F

4. 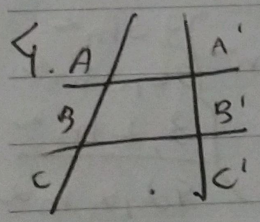

$AB = 4cm$ $A'B' = 8cm$ $\quad 4 \times 8$ $\quad 4x = 16$

$BC = 2cm$ $B'C = ?$ $\quad 2 \quad x$ $\quad x = 4cm$

5. Paralelogramo é um quadrilátero com lados paralelos, então o losango é um paralelogramo.

6. $\frac{250}{x} = \frac{200}{(x+40)}$ $\quad 250x + 10000 = 200x$

250

$250x = 200 \cdot (x+40)$

$\frac{x}{x} + 40 = \frac{200}{250}$ $\quad 250x = 200x + 8000$

$250x - 200x = 8000$

$50x = 8000x = 160$ resposta letra A