Back

Module 2 Quiz

Graded Quiz • 50 min • 10 total points

Due Jan 15, 11:59 PM EST

Item Navigation

Module 2 Quiz

Quiz • 50 min

Review Learning Objectives

Submit your assignment

Due Jan 15, 11:59 PM EST

Attempts 3 every 8 hours

Receive grade

To Pass 80% or higher

Your grade

100%

View Feedback

We keep your highest score

1.

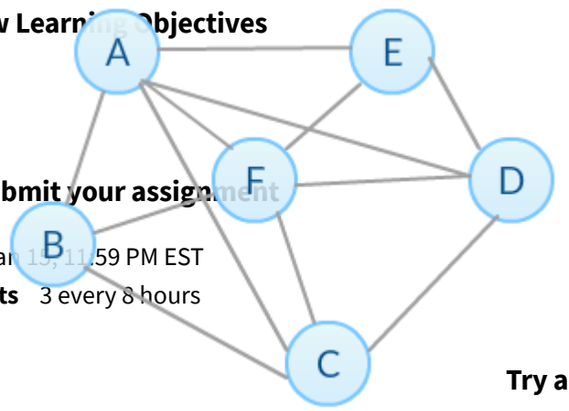

Consider the given network. What is the value of node F's local clustering coefficient? **1 point**

- 0.5
- 0.6
- 0.7
- 0.8

Try again

2. Given the following two networks, which of the following is True? **1 point**

Like **Dislike** **Report an issue**

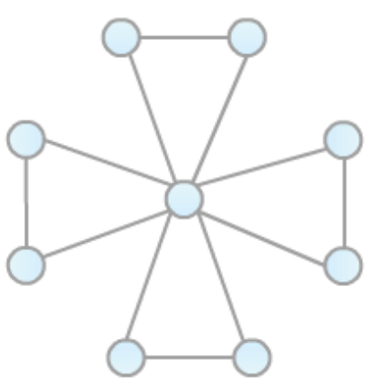

(A)

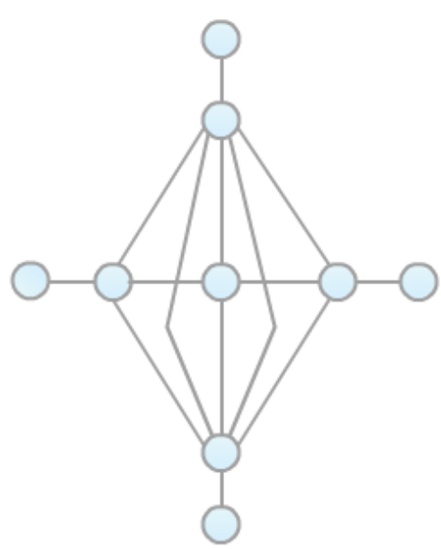

(B)