# Lab 0: Exercises on paper

Complete these exercises without programming or the internet.

Place 8 queens on this chessboard so no 2 queens can attack each other.

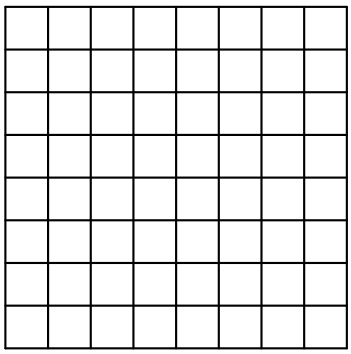

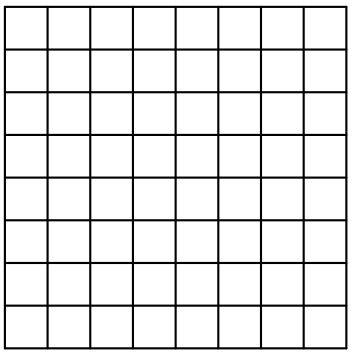

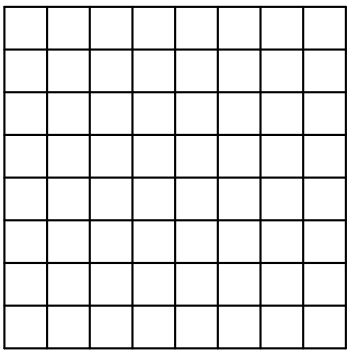

Draw the shortest line that connects all dots and returns to its origin.

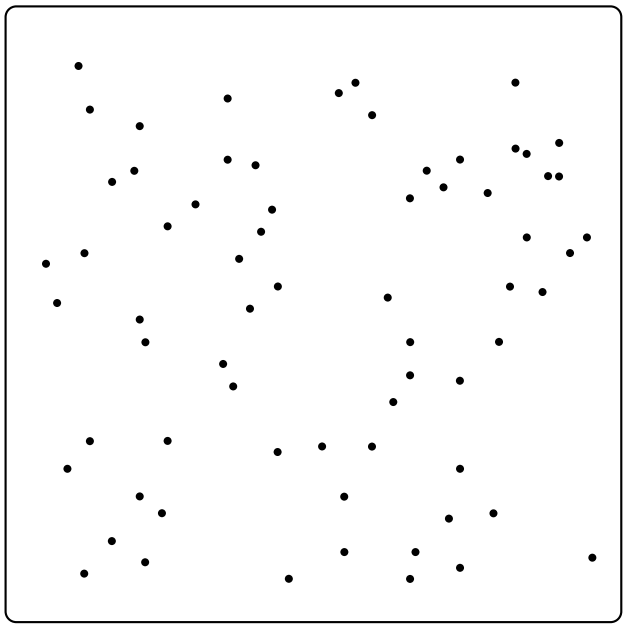

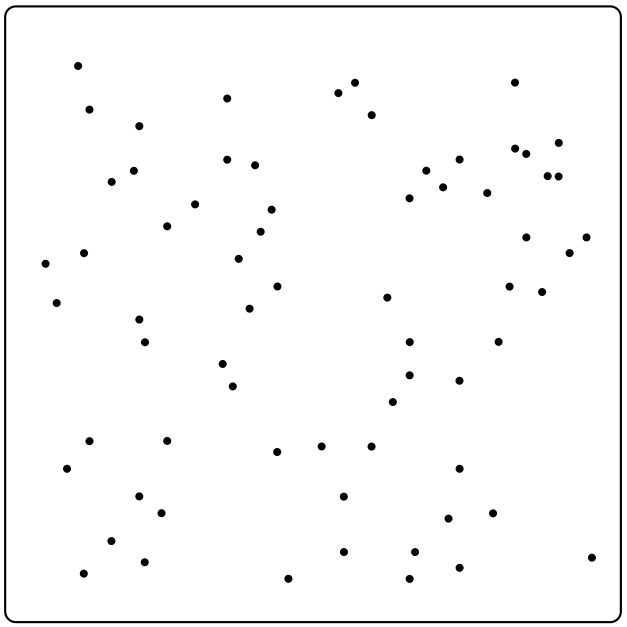

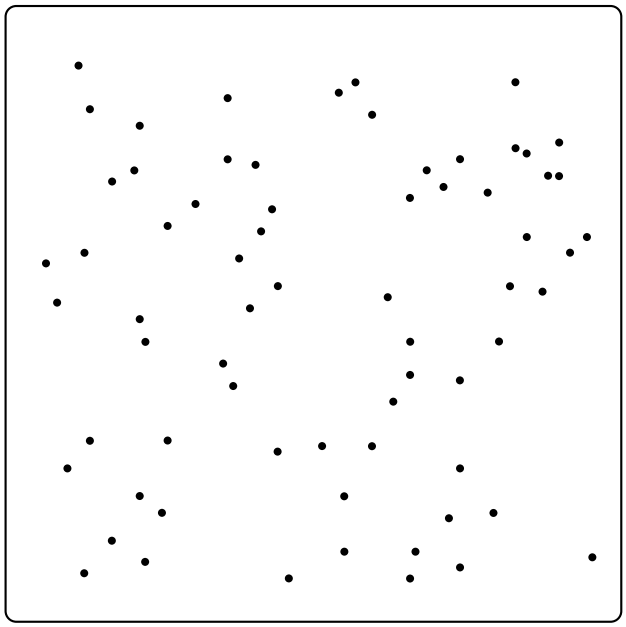

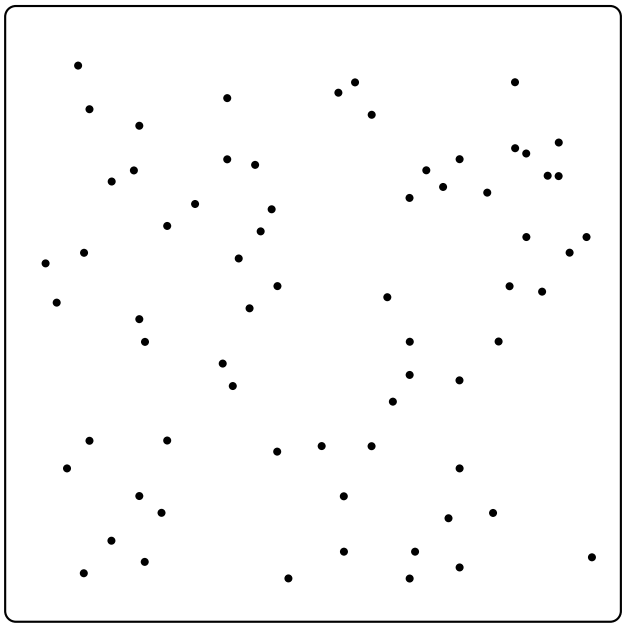