THE UNIVERSITY of ADELAIDE

Mock Examination Do Not Use!

001956 / 102691	**Computer Systems - UG / PG** **COMP SCI 2000 / 7081**

Official Reading Time:	10 mins
Writing Time:	120 mins
Total Duration:	130 mins

Questions	**Time**	**Marks**
Answer all 12 questions	120 mins	120 marks
		120 Total

Assignment Project Exam Help
https://eduassistpro.github.io/
Add WeChat edu_assist_pro

Instructions for Ca

- This is a Closed-book examination.
- Begin each answer on a new page.
- Examination material must not be removed from the examination room.

Materials

- Foreign Language Dictionaries are Permitted for Translation Only

DO NOT COMMENCE WRITING UNTIL INSTRUCTED TO DO SO

Mock Examination Do Not Use!

Basic Gates and Boolean Logic

Question 1

(a)

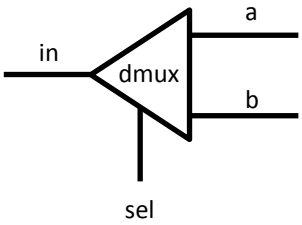

Published in Mock Exam
The following diagram shows a one bit de-multiplexor (dmux) chip.

This chip directs the signal from `in` to either `a` or `b` depending on the value of `sel`. The non selected ouput is zero.

Now, given the 1-bit dmux above, draw an implementation for a dmux with four outputs and a two-bit selector. In your diagram assume that `in` remains as one bit.

[4 marks]

[Total for Question 1: 4 marks]

Assignment Project Exam Help

https://eduassistpro.github.io/

Add WeChat edu_assist_pro

Mock Examination Do Not Use!

Boolean Arithmetic and ALU design

Question 2

For the following questions you may find the information in Figures 1 and 2 in the appendix of this paper useful.

(a)

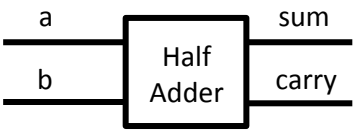

Published in Mock Exam
The following is a diagram the interface of a 1 bit half-adder:

a half-adder sums its two input bits to produce a sum bit and a carry bit.

Answer the following:

i.

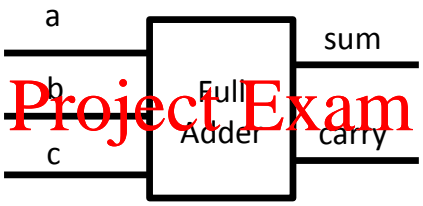

Draw an implementation of a full-adder chip composed from half-adder chips and/or other gates. Recall that the interface for a full adder is:

Assignment Project Exam Help
https://eduassistpro.github.io/

[7 marks]

ii. Write the code in the PARTS sectio ull-adder you defined in your answer to part (i) above. In yo assume that the inputs to the full adder are as lab above.

Add WeChat edu_assist_pro

[6 marks]

[Total for Question 2: 13 marks]

Mock Examination Do Not Use!

Sequential Logic

Question 3

(a)

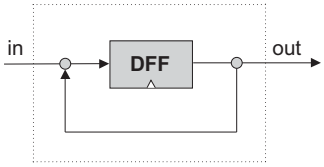

Published in Mock Exam
Look at the following diagram for an invalid design for a 1-bit register from figure 3.1 of the textbook.

Answer the following.

i. Briefly explain what is wrong with the design of the register above.
[2 marks]

ii. Draw a correct design for the 1-bit register above and write down the equality that explains the relationship between the `in` and `out` wires.
[4 marks]

[Total for Question 3: 6 marks]

Assignment Project Exam Help

Hack Assembler and Machine Code

Question 4

For the followin
and 8 in the appen

https://eduassistpro.github.io/

(a) **Published in Mock Exam**
Look at the following Hack machine code:

Add WeChat edu_assist_pro

```
0000000000010000
1111110010001000
1111110000010000
0000000000000000
1110001100000001
0000000000000101
1110101010000111
```

Answer the following:

i. Using the instruction formats in Figures 3, 4, 5, 6, and 7 as a guide, write down the Hack assember instructions that are equivalent to this code.
[7 marks]

ii. Describe what the machine code does.
[3 marks]

[Total for Question 4: 10 marks]

Mock Examination Do Not Use!

Computer Architecture

Question 5

For the following questions you may find the information in Figures 1, 2, 3, 4, 5, 6, 7 and 8 in the appendix of this paper useful.

(a) **Published in Mock Exam**
Look at the following partial diagram of a Hack CPU taken from Figure 5.9 of the textbook:

Assignment Project Exam Help

https://eduassistpro.github.io/

Some of the control logic is missing from this diagr
and wires are marked with a ⓒ symb ction of
missing control logic is marked with a large now about
Hack instruction formats and ALU design, describe in detail what this missing control logic is.

Add WeChat edu_assist_pro

Hint: feel free to use the figures in the appendix for some of the information you need.

[6 marks]

[Total for Question 5: 6 marks]

Mock Examination Do Not Use!

Assembler

Question 6

(a) **Published in Mock Exam**
Look at the following Hack assembler code:

```
        @X
        D=M
        @END
        D;JGE
        @X
        M=-M
(END)
        @END
        0;JMP
```

Hand-assemble this code by writing out the binary machine code the assembler would produce. For this question you may find the information in Figures 3, 4, 5, 6, and 7 useful.

[9 marks]

[Total for Question 6: 9 marks]

Assignment Project Exam Help

Virtual Machine - Expressions

Question 7

(a) **Publishe**
Translat -
guage:

https://eduassistpro.github.io/

```
let d = ((2 - x) * y) + 5
```

Add WeChat edu_assist_pro

The variables d, x and y are in memory segment exes 2,5 and 7 respectively. Assume there is a function named *multiply* that will take two arguments and return the result of multiplying the two numbers together.

[8 marks]

[Total for Question 7: 8 marks]

Mock Examination Do Not Use!

Virtual Machine - Subroutines

Question 8

(a) **Published in Mock Exam**
The Hack Virtual Machine language provides three function related commands:

- call f m
- function f n
- return

i. Briefly describe what the function command does during program execution.

[2 marks]

ii. Briefly describe what the call command does during program execution.

[7 marks]

iii. Briefly describe what the return command does during program execution.

[8 marks]

(b) **Published in Mock Exam**
The Hack Virtual Machine allocates an area of the stack for each active function call. Briefly describe the structure of one of these stack frames immediately after the execution of the function command in a **Jack** method that is declared

Assignment Project Exam Help

[9 marks]

https://eduassistpro.github.io/

[Question 8: 26 marks]

Jack

Add WeChat edu_assist_pro

Question 9

(a) **Published in Mock Exam**
Write a **Jack** program that calls a recursive function to calculate the 7th fibonacci number. The result must be placed in an int variable x.

[8 marks]

[Total for Question 9: 8 marks]

Mock Examination Do Not Use!

Parsing

Question 10

(a) **Published in Mock Exam**
Show the two symbol tables for the following code just ater the last variable declaration in the method has been parsed.

```
class BankAccount
{
        // Class variables
        static string key ;
        static int nAccounts ;

        // Instance variables ;
        field string owner ;
        field int balance ;

        method void transfer(int sum, BankAccount b2)
        {
                var Date due ;
                var int j ;

                let i = sum ;

}
```

Assignment Project Exam Help
https://eduassistpro.github.io/
Add WeChat edu_assist_pro

[10 marks]

0: 10 marks]

Code Generation

Question 11

(a) **Published in Mock Exam**
Consider the following **Jack** method:

```
method int useless(String x, String y)
{
        var Array local1 ;
        var int local0 ;
        var string local3 ;
}
```

What Hack Virtual Machine language code would implement the following Jack program fragments if they were in the body of the method `useless`?

i. `let local1[7] = x ;`

[6 marks]

ii. `return local0 + 1 ;`

[4 marks]

[Total for Question 11: 10 marks]

Mock Examination Do Not Use!

Jack OS, Optimisation

Question 12

(a) **Published in Mock Exam**
How do caches take advantage of temporal and spatial locality to improve the performance of a computer?

[4 marks]

(b) **Published in Mock Exam**
What determines the minimum length of a clock cycle in a processor?

[2 marks]

(c) **Published in Mock Exam**
The Jack Operating System provides a small number of libraries that extend the functionality of the Jack programming language. Excluding support for graphical user interfaces, identify two operating system services that are not provided by the Jack OS but are provided by Linux. In each case explain why the service is important.

[4 marks]

[Total for Question 12: 10 marks]

Assignment Project Exam Help

https://eduassistpro.github.io/

Add WeChat edu_assist_pro

Mock Examination Do Not Use!

APPENDICES

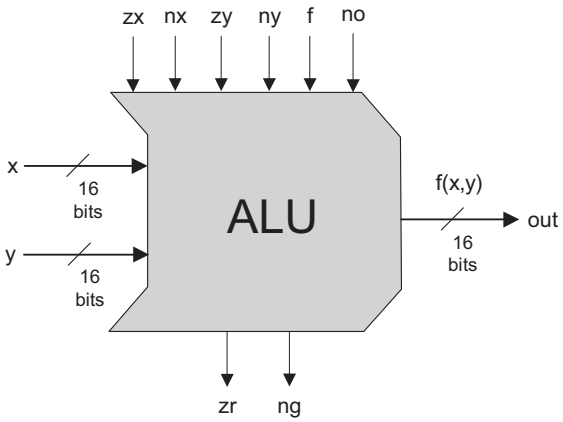

Figure 1: An interface diagram for the ALU. From figure 2.5 of the textbook.

Assignment Project Exam Help

These bits instruct how to preset the x input	These bits instruct how to preset the y input	This bit selects between + / And	This bit instructs how to postset out	Resulting ALU output
zx	nx	zy	ny	f	no	out=
if zx then x=0	then x=!x	then y=0	then y=!y	else o	then	
1	0	1	0	1		0
1	1	1	1	1		1
1	1	1	0	1		1
0	0	1	1	0	0	x
1	1	0	0	0	0	y
0	0	1	1	0	1	!x
1	1	0	0	0	1	!y
0	0	1	1	1	1	-x
1	1	0	0	1	1	-y
0	1	1	1	1	1	x+1
1	1	0	1	1	1	y+1
0	0	1	1	1	0	x-1
1	1	0	0	1	0	y-1
0	0	0	0	1	0	x+y
0	1	0	0	1	1	x-y
0	0	0	1	1	1	y-x
0	0	0	0	0	0	x&y
0	1	0	1	0	1	x|y

https://eduassistpro.github.io/
Add WeChat edu_assist_pro

Figure 2: The Hack ALU truth table. From figure 2.6 of the textbook.

Mock Examination Do Not Use!

A-instruction: *@value* // Where *value* is either a non-negative decimal number
// or a symbol referring to such number.

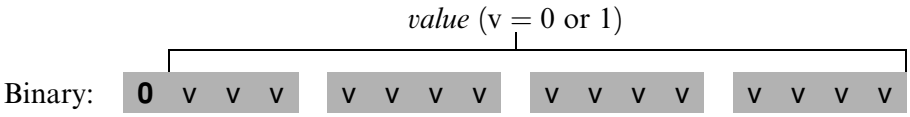

Figure 3: The format of an A-instruction. From page 64 of the text book.

C-instruction: *dest=comp;jump* // Either the *dest* or *jump* fields may be empty.
// If *dest* is empty, the "=" is omitted;
// If *jump* is empty, the ";" is omitted.

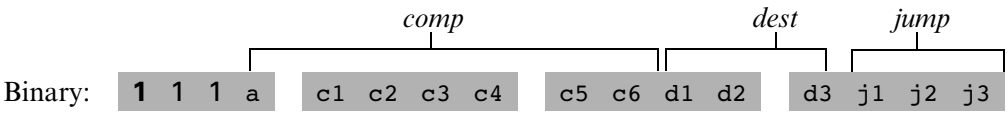

Figure 4: The format of an C-instruction. From page 66 of the text book.

Assignment Project Exam Help

https://eduassistpro.github.io/

(w a=1)

comp *mnemonic*							*monic*
0	0	0	0	1	0	1	
1	1	1	1	1	1	1	
-1	1	1	1	0	1	0	
D	0	0	1	1	0	0	
A	1	1	0	0	0	0	M
!D	0	0	1	1	0	1	
!A	1	1	0	0	0	1	!M
-D	0	0	1	1	1	1	
-A	1	1	0	0	1	1	-M
D+1	0	1	1	1	1	1	
A+1	1	1	0	1	1	1	M+1
D-1	0	0	1	1	1	0	
A-1	1	1	0	0	1	0	M-1
D+A	0	0	0	0	1	0	D+M
D-A	0	1	0	0	1	1	D-M
A-D	0	0	0	1	1	1	M-D
D&A	0	0	0	0	0	0	D&M
D|A	0	1	0	1	0	1	D|M

Add WeChat edu_assist_pro

Figure 5: The meaning of C-instruction Fields. From figure 4.3 of the textbook.

Mock Examination Do Not Use!

d1	d2	d3	*Mnemonic*	*Destination (where to store the computed value)*
0	0	0	null	The value is not stored anywhere
0	0	1	M	Memory[A] (memory register addressed by A)
0	1	0	D	D register
0	1	1	MD	Memory[A] and D register
1	0	0	A	A register
1	0	1	AM	A register and Memory[A]
1	1	0	AD	A register and D register
1	1	1	AMD	A register, Memory[A], and D register

Figure 6: The meaning of the destination bits of the C-instruction From figure 4.4 of the textbook.

j1 ($out < 0$)	j2 ($out = 0$)	j3 ($out > 0$)	Mnemonic	Effect
0	0	0	null	No jump
0	0	1	JGT	If $out > 0$ jump
0	1	0	JEQ	If $out = 0$ jump
0	1	1	JGE	If $out \geq 0$ jump
1	0	0	JLT	If $out < 0$ jump
1			E	
1			E	
1			E	

Figure 4.5 The *jump* field of the *C*-instruction. *Out* refers to the ALU output (resulting from the instruction's *comp* part), and *jump* implies "co
addressed by the A register."

Assignment Project Exam Help
https://eduassistpro.github.io/
Add WeChat edu_assist_pro

Figure 7: The meaning of the jump bits of the C-instruction From fi
textbook.

Label	*RAM address*
SP	0
LCL	1
ARG	2
THIS	3
THAT	4
R0-R15	0-15
SCREEN	16384
KBD	24576

Figure 8: The predefined symbols in Hack Assembly language. From page 110 of the text book.

Mock Examination Do Not Use!

Lexical Elements

```
keyword          ::= 'class' | 'constructor' | 'function' | 'method' | \
                     'field' | 'static' | 'var' | 'int' | 'char' | \
                     'boolean' | 'void' | 'true' | 'false' | 'null' | \
                     'this' | 'let' | 'do' | 'if' | 'else' | 'while' | \
                     'return'
symbol           ::= '{' | '}' | '(' | ')' | '[' | ']' | '.' | \
                     ',' | ';' | '+' | '-' | '*' | '/' | '&' | \
                     '|' | '<' | '>' | '=' | '~' | '
integerConstant ::= A decimal number in the range 0 .. 32767
stringConstant  ::= '"' A sequence of Unicode characters not including
                        double quote or newline '"'
identifier       ::= A sequence of letters, digits and underscore ('_')
                     not starting with a digit.
```

Statements

```
statements       ::= statement*
statement        ::= letStatement | ifStatement | whileStatement | \
                     doStatement | returnStatement
letStatement     ::= 'let' varName ('[' expression ']')? '=' expression ';'
ifStatement      ::= 'if' '(' ex

whileStatement ::=
doStatement      ::= 'do' subroutineCall ';'
returnStatement ::= 'return' expression? ';'
```

Assignment Project Exam Help
https://eduassistpro.github.io/
Add WeChat edu_assist_pro

Expressions

```
expression       ::= term (op term)*
term             ::= integerConstant | stringConstant | \
                     keywordConstant | varName | \
                     varName '[' expression ']' | subroutineCall | \
                     '(' expression ')' |  unaryOp term
subroutineCall   ::= subroutineName '(' expressionList ')' |  \
                     (className | varName) '.' subroutineName '(' expressionList ')'
expressionList   ::= (expression (',' expression)*)?
op               ::= '+' | '-' | '*' | '/' | '&' | '|' | '<' | '>' | '='
unaryOp          ::= '-' | '~'
keywordConstant ::= 'true' | 'false' | 'null' | 'this'
varName          ::= identifier
```

Figure 9: The Jack grammar. From figure 10.5 of the textbook.

END OF EXAMINATION PAPER