Audio Filter

EE23BTECH11037 - M Esha *

I. Software Installation

I.1 Run the following commands(for laptop)

```
sudo apt−get update
sudo apt−get install libffi−dev libsndfile1
    python3−scipy python3−numpy python3−
    matplotlib
sudo pip install cffi pysoundfile
```

I.2 Run the following commands(for termex(mobile))

```
apt−get update
apt−get install libffi−dev libsndfile1 python3−
    scipy python3−numpy python3−
    matplotlib
apt install python3−cffi python3−soundfile
```

II. Digital Filter

II.1 The sound file used for this code is obtained from the below link

```
https://github.com/Eshamankar/Audio−Filter/
    tree/main/codes/Esha1.wav
```

II.

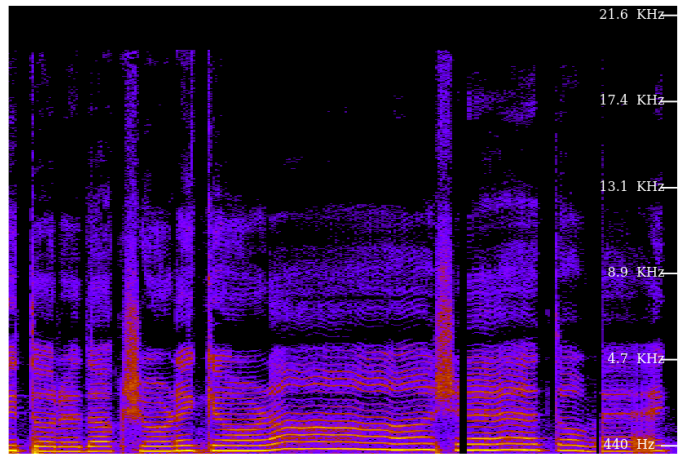

Fig. 1. Spectrogram of the audio file before Filtering

2 You will find a spectrogram at https://academo.org/demos/spectrum-analyzer. Upload the sound file that you downloaded in Problem in the spectrogram and play. Observe the spectrogram. What do you find?

Solution: The audio file is analyzed using spectrogram using the online platform https://academo.org/demos/spectrum-analyzer.
There are a lot of yellow lines between 440 Hz to 5KHz. These represent the synthesizer key tones. Also, the key strokes are audible along with background noise.

II.3 A Python Code is written to achieve Audio Noise Filtering

```
import soundfile as sf
from scipy import signal
```

```
#read .wav file
input_signal,fs = sf.read('Esha1.wav')

#sampling frequency of Input signal
sampl_freq=fs

#order of the filter
order=4

#cutoff frquency 4kHz
cutoff_freq=5000.0

#digital frequency
Wn=2*cutoff_freq/sampl_freq

# b and a are numerator and denominator
    polynomials respectively
b, a = signal.butter(order,Wn, 'low')
print(a);
print(b);

#filter the input signal with butterworth filter
#output_signal = signal.filtfilt(b, a,
    input_signal)
output_signal = signal.lfilter(b, a,
    input_signal)
```

```
#write the output signal into .wav file
sf.write('eshafiltered.wav', output_signal, fs)
```

II.

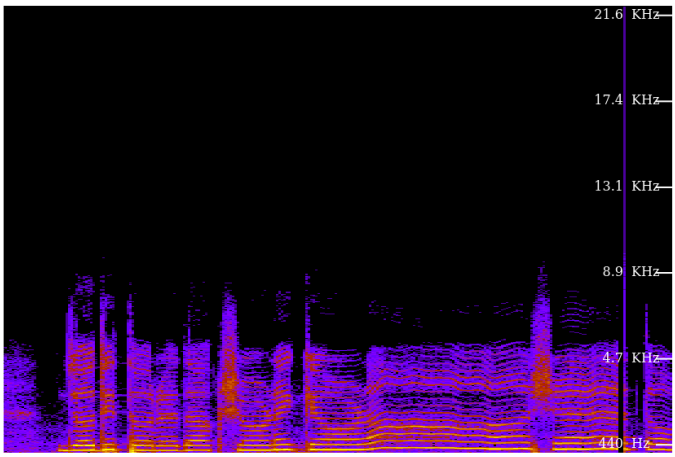

Fig. 2. Spectrogram of the audio file before Filtering

4 The output of the python script in Problem **??** is the audio file filtered.wav. Play the file in the spectrogram in Problem II.2. What do you observe?
Solution: The key strokes as well as background noise is subdued in the audio. Also, the signal is blank for frequencies above 5 kHz.

III. Difference Equation

III.1 Let

$$x(n) = \left\{ \underset{\uparrow}{1}, 2, 3, 4, 2, 1 \right\} \tag{1}$$

Sketch $x(n)$.

III.

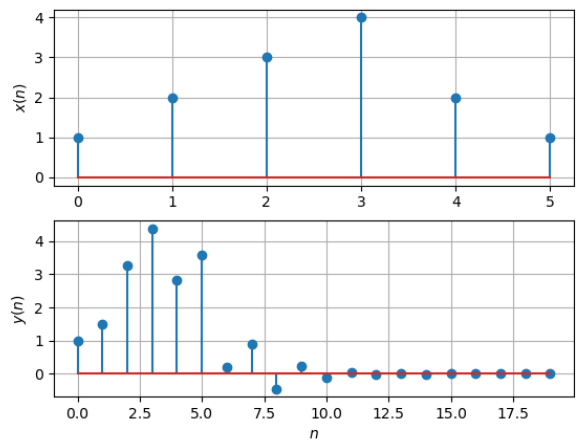

Fig. 3. Plot of $x(n)$ and $y(n)$

2 Let

$$y(n) + \frac{1}{2}y(n-1) = x(n) + x(n-2), \quad y(n) = 0, n < 0 \tag{2}$$

Sketch $y(n)$.
Solve
Solution: The C code calculates $y(n)$ and generates values in a text file.

```
https://github.com/Eshamankar/Audio−Filter/
    tree/main/codes/n.c
```

The following code plots (1) and (2)

```
https://github.com/Eshamankar/Audio−Filter/
    tree/main/codes/n.py
```

IV. Z-Transform

IV.1 The Z-transform of $x(n)$ is defined as

$$X(z) = \mathcal{Z}\{x(n)\} = \sum_{n=-\infty}^{\infty} x(n)z^{-n} \tag{3}$$

Show that

$$\mathcal{Z}\{x(n-1)\} = z^{-1}X(z) \tag{4}$$

and find

$$\mathcal{Z}\{x(n-k)\} \tag{5}$$

Solution: From (3),

$$\mathcal{Z}\{x(n-1)\} = \sum_{n=-\infty}^{\infty} x(n-1)z^{-n} \tag{6}$$

$$\text{Lets, take } n-1 = k \tag{7}$$

$$= \sum_{k=-\infty}^{\infty} x(k)z^{-(k+1)} \tag{8}$$

$$= z^{-1} \sum_{k=-\infty}^{\infty} x(k)z^{-k} \tag{9}$$

$$= z^{-1}X(z) \tag{10}$$

resulting in (4). Similarly, it can be shown that

$$\implies \mathcal{Z}\{x(n-k)\} = z^{-k}X(z) \tag{11}$$

IV.2 Find

$$H(z) = \frac{Y(z)}{X(z)} \tag{12}$$

from (2) assuming that the Z-transform is a linear operation.

Solution: Applying (11) in (2),

$$Y(z) + \frac{1}{2}z^{-1}Y(z) = X(z) + z^{-2}X(z) \tag{13}$$

$$\implies \frac{Y(z)}{X(z)} = \frac{1 + z^{-2}}{1 + \frac{1}{2}z^{-1}} \tag{14}$$

IV.3 Find the Z transform of

$$\delta(n) = \begin{cases} 1 & n = 0 \\ 0 & \text{otherwise} \end{cases} \tag{15}$$

and show that the Z-transform of

$$u(n) = \begin{cases} 1 & n \geq 0 \\ 0 & \text{otherwise} \end{cases} \tag{16}$$

is

$$U(z) = \frac{1}{1 - z^{-1}}, \quad |z| > 1 \tag{17}$$

Solution: It is easy to show that

$$\delta(n) \overset{\mathcal{Z}}{\leftrightarrow} 1 \tag{18}$$

and from (16),

$$U(z) = \sum_{n=0}^{\infty} z^{-n} \tag{19}$$

$$= \frac{1}{1 - z^{-1}}, \quad |z| > 1 \tag{20}$$

using the formula for the sum of an infinite geometric progression.

IV.4 Show that

$$a^n u(n) \overset{\mathcal{Z}}{\leftrightarrow} \frac{1}{1 - az^{-1}} \quad |z| > |a| \tag{21}$$

Solution:

$$a^n u(n) \overset{\mathcal{Z}}{\leftrightarrow} \sum_{n=-\infty}^{\infty} a^n u(n) z^{-n} \tag{22}$$

$$= \sum_{n=0}^{\infty} a^n z^{-n} \tag{23}$$

$$= 1 + az^{-1} + a^2 z^{-2} + ... \tag{24}$$

$$= \frac{1}{1 - az^{-1}} \quad |z| > |a| \tag{25}$$

IV.5 Let

$$H\left(e^{j\omega}\right) = H\left(z = e^{j\omega}\right). \tag{26}$$

Plot $\left|H\left(e^{j\omega}\right)\right|$. Comment. $H(e^{j\omega})$ is known as the *Discret Time Fourier Transform* (DTFT) of $x(n)$.

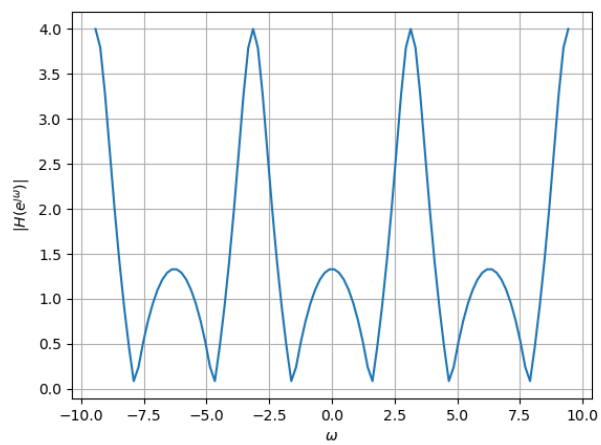

Fig. 4. $\left|H\left(e^{j\omega}\right)\right|$

Solution: The following code plots the magnitude of transfer function.

```
https://github.com/Eshamankar/Audio−Filter/
    tree/main/codes/m.py
```

Substituting $z = e^{j\omega}$ in (14), we get

$$\left|H\left(e^{j\omega}\right)\right| = \left|\frac{1 + e^{-2j\omega}}{1 + \frac{1}{2}e^{-j\omega}}\right| \tag{27}$$

$$= \sqrt{\frac{(1 + \cos 2\omega)^2 + (\sin 2\omega)^2}{\left(1 + \frac{1}{2}\cos\omega\right)^2 + \left(\frac{1}{2}\sin\omega\right)^2}} \tag{28}$$

$$= \frac{4|\cos\omega|}{\sqrt{5 + 4\cos\omega}} \tag{29}$$

$$\left|H\left(e^{j(\omega+2\pi)}\right)\right| = \frac{4|\cos(\omega + 2\pi)|}{\sqrt{5 + 4\cos(\omega + 2\pi)}} \tag{30}$$

$$= \frac{4|\cos\omega|}{\sqrt{5 + 4\cos\omega}} \tag{31}$$

$$= \left|H\left(e^{j\omega}\right)\right| \tag{32}$$

Therefore its fundamental period is 2π , which verifies that DTFT of a signal is always periodic.

V. Impulse Response

V.1 Find an expression for $h(n)$ using $H(z)$, given that

$$h(n) \overset{\mathcal{Z}}{\leftrightarrow} H(z) \tag{33}$$

and there is a one to one relationship between $h(n)$ and $H(z)$. $h(n)$ is known as the *impulse*

response of the system defined by (2).
Solution: From (14),

$$H(z) = \frac{1}{1+\frac{1}{2}z^{-1}} + \frac{z^{-2}}{1+\frac{1}{2}z^{-1}} \tag{34}$$

$$\implies h(n) = \left(-\frac{1}{2}\right)^{n} u(n) + \left(-\frac{1}{2}\right)^{n-2} u(n-2) \tag{35}$$

using (21) and (11).

V.

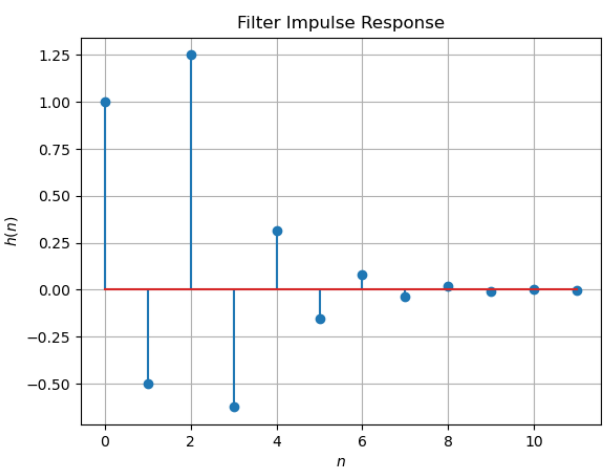

Fig. 5. $h(n)$ as the inverse of $H(z)$

2 Sketch $h(n)$. Is it bounded? Convergent?
Solution:

$$h(n) = \left(-\frac{1}{2}\right)^{n} u(n) + \left(-\frac{1}{2}\right)^{n-2} u(n-2) \tag{36}$$

$$h(n) \text{ is convergent equation} \tag{37}$$

$$\left(\frac{-1}{2}\right)^{n} \to 0, \text{ when } n \to \infty \text{ So,} \tag{38}$$

$$h(n) \to 0, \text{ when } n \to \infty \tag{39}$$

The following code plots $h(n)$

```
https://github.com/Eshamankar/Audio−Filter/
    tree/main/codes/l.py
```

V.3 The system with $h(n)$ is defined to be stable if

$$\sum_{n=-\infty}^{\infty} h(n) < \infty \tag{40}$$

Is the system defined by (2) stable for the impulse response in (33)?

Solution: For stable system (40) should converge.
By using ratio test for convergence:

$$\lim_{n\to\infty} \left| \frac{h(n+1)}{h(n)} \right| < 1 \tag{41}$$

$$\tag{42}$$

For large n

$$u(n) = u(n-2) = 1 \tag{43}$$

$$\lim_{n\to\infty} \left(\frac{h(n+1)}{h(n)} \right) = 1/2 < 1 \tag{44}$$

Hence it is stable.

V.

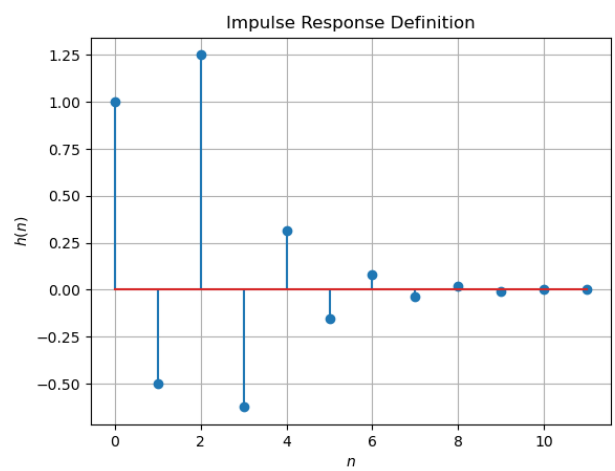

Fig. 6. $h(n)$ from the definition is same as Fig. 5

4 Compute and sketch $h(n)$ using

$$h(n) + \frac{1}{2}h(n-1) = \delta(n) + \delta(n-2), \tag{45}$$

This is the definition of $h(n)$.
Solution:
Definition of $h(n)$: The output of the system when $\delta(n)$ is given as input.

The following code plots Fig. 6. Note that this is the same as Fig. 5.

```
https://github.com/Eshamankar/Audio−Filter/
    tree/main/codes/k.py
```

V.5 Compute

$$y(n) = x(n) * h(n) = \sum_{n=-\infty}^{\infty} x(k)h(n-k) \tag{46}$$

Comment. The operation in (46) is known as *convolution*.

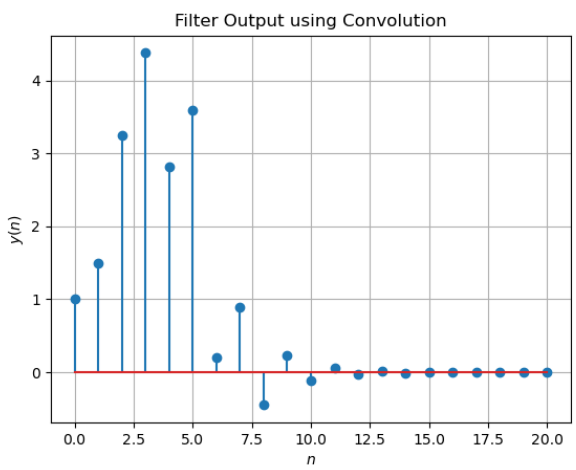

Fig. 7. $y(n)$ from the definition of convolution

Solution: The following code plots Fig. 7. Note that this is the same as $y(n)$ in Fig. 3.

```
https://github.com/Eshamankar/Audio−Filter/
    tree/main/codes/p.py
```

V.6 Show that

$$y(n) = \sum_{n=-\infty}^{\infty} x(n-k)h(k) \tag{47}$$

Solution: In (46), we substitute $k = n - k$ to get

$$y(n) = \sum_{k=-\infty}^{\infty} x(k)\,h(n-k) \tag{48}$$

$$= \sum_{n-k=-\infty}^{\infty} x(n-k)\,h(k) \tag{49}$$

$$\implies y(n) = \sum_{k=-\infty}^{\infty} x(n-k)\,h(k) \tag{50}$$

Hence,proved

VI. DFT and FFT

VI.1 Compute

$$X(k) \triangleq \sum_{n=0}^{N-1} x(n)e^{-\jmath 2\pi kn/N}, \quad k = 0, 1, \ldots, N-1 \tag{51}$$

and $H(k)$ using $h(n)$.
Solution:

$$h(n) = \left(-\frac{1}{2}\right)^{n} u(n) + \left(-\frac{1}{2}\right)^{n-2} u(n-2) \tag{52}$$

$$H(k) = \sum_{n=0}^{N-1} h(n)e^{-\jmath 2\pi kn/N}, \quad k = 0, 1, \ldots, N-1 \tag{53}$$

VI.2 Compute

$$Y(k) = X(k)H(k) \tag{54}$$

VI.3 Compute

$$y(n) = \frac{1}{N}\sum_{k=0}^{N-1} Y(k)\cdot e^{\jmath 2\pi kn/N}, \quad n = 0, 1, \ldots, N-1 \tag{55}$$

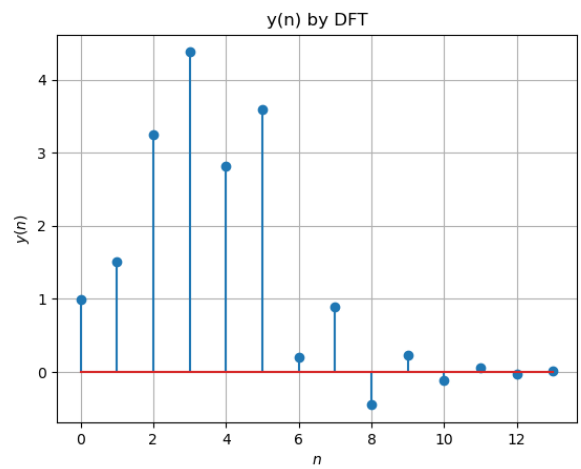

Fig. 8. $y(n)$ obtained from IDFT is plotted

Solution: The above three questions are solved using the code below.

```
https://github.com/Eshamankar/Audio−Filter/
    tree/main/codes/q.py
```

VI.4 Repeat the previous exercise by computing $X(k), H(k)$ and $y(n)$ through FFT and IFFT.
Solution: The solution of this question can be found in the code below.

```
https://github.com/Eshamankar/Audio−Filter/
    tree/main/codes/r.py
```

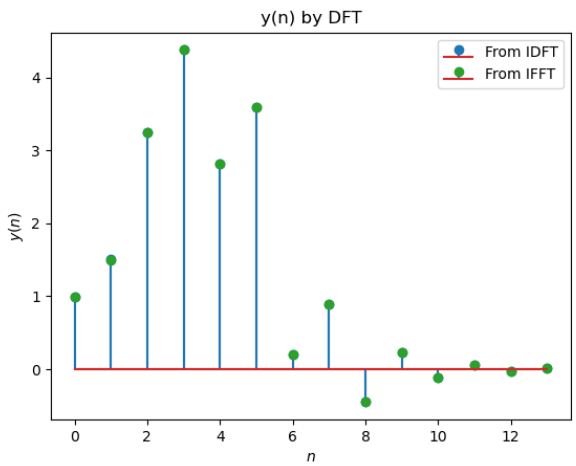

Fig. 9. $y(n)$ obtained from IDFT and IFFT is plotted and verified

This code verifies the result by plotting the obtained result with the result obtained by DFT.

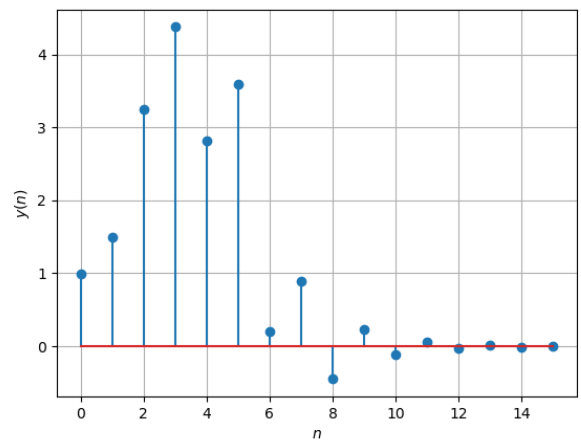

Fig. 10. $y(n)$ obtained from DFT Matrix

VI.5 Wherever possible, express all the above equations as matrix equations.
Solution: The DFT matrix is defined as :

$$\mathbf{W} = \begin{pmatrix} \omega^0 & \omega^0 & \dots & \omega^0 \\ \omega^0 & \omega^1 & \dots & \omega^{N-1} \\ \vdots & \vdots & \ddots & \vdots \\ \omega^0 & \omega^{N-1} & \dots & \omega^{(N-1)(N-1)} \end{pmatrix} \tag{56}$$

where $\omega = e^{-\frac{j2\pi}{N}}$. Now any DFT equation can be written as

$$\mathbf{X} = \mathbf{W}\mathbf{x} \tag{57}$$

where

$$\mathbf{x} = \begin{pmatrix} x(0) \\ x(1) \\ \vdots \\ x(n-1) \end{pmatrix} \tag{58}$$

$$\mathbf{X} = \begin{pmatrix} X(0) \\ X(1) \\ \vdots \\ X(n-1) \end{pmatrix} \tag{59}$$

Thus we can rewrite (54) as:

$$\mathbf{Y} = \mathbf{X} \odot \mathbf{H} = (\mathbf{W}\mathbf{x}) \odot (\mathbf{W}\mathbf{h}) \tag{60}$$

where the $\odot$ represents the Hadamard product which performs element-wise multiplication.

```
https://github.com/Eshamankar/Audio−Filter/
    tree/main/codes/s.py
```

VII. EXERCISES

Answer the following questions by looking at the python code in Problem II.3.

VII.1 The command

```
output_signal = signal.lfilter(b, a,
    input_signal)
```

in Problem II.3 is executed through the following difference equation

$$\sum_{m=0}^{M} a(m)\, y(n-m) = \sum_{k=0}^{N} b(k)\, x(n-k) \tag{61}$$

where the input signal is $x(n)$ and the output signal is $y(n)$ with initial values all 0. Replace **signal. filtfilt** with your own routine and verify.

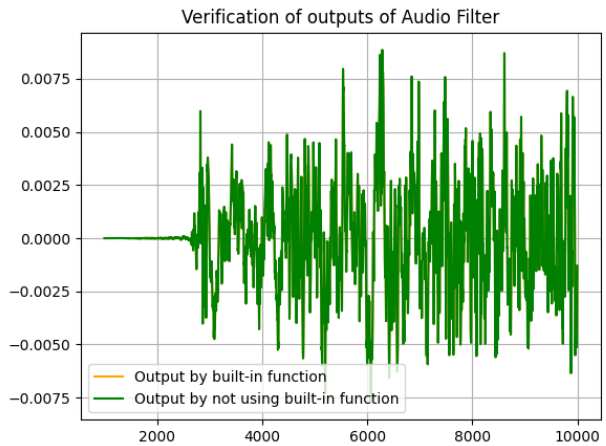

Fig. 11. Both the outputs using and without using function overlap

Solution: The below code gives the output of an Audio Filter without using the built in function signal.lfilter.

```
https://github.com/Eshamankar/Audio−Filter/
    tree/main/codes/t.py
```

VII.2 Repeat all the exercises in the previous sections for the above a and b.
Solution: The code in II.3 generates the values of a and b which can be used to generate a difference equation.
And,

$$M = 5 \tag{62}$$

$$N = 5 \tag{63}$$

From 61

$$a(0)\,y(n) + a(1)\,y(n-1) + a(2)\,y(n-2) + a(3)\,y(n-3) + a(4)\,y(n-4) = b(0)\,x(n) + b(1)\,x(n-1) + b(2)\,x(n-2) + b(3)\,x(n-3) + b(4)\,x(n-4) \tag{64}$$

Difference Equation is given by :

$$\begin{aligned} &y(n) - (2.15448443)\,y(n-1) + (1.98942448)\,y(n-2) \\ &- (0.86509739)\,y(n-3) + (0.14814218)\,y(n-4) \\ &= \left(0.00737405 \times 10^{-5}\right) x(n) + \left(0.02949621 \times 10^{-}\right. \\ &+ \left(0.04424432 \times 10^{-5}\right) x(n-2) + \left(0.02949621 \times\right. \\ &+ \left(0.00737405 \times 10^{-5}\right) x(n-4) \end{aligned} \tag{65}$$

From (61)

$$H(z) = \frac{b_0 + b_1 z^{-1} + b_2 z^{-2} + \ldots + b_M z^{-N}}{a_0 + a_1 z^{-1} + a_2 z^{-2} + \ldots + a_N z^{-M}} \tag{66}$$

$$H(z) = \frac{\sum_{k=0}^{N} b(k) z^{-k}}{\sum_{k=0}^{M} a(k) z^{-k}} \tag{67}$$

Partial fraction on (67) can be generalised as:

$$H(z) = \sum_i \frac{r(i)}{1 - p(i) z^{-1}} + \sum_j k(j) z^{-j} \tag{68}$$

Now,

$$a^n u(n) \overset{\mathcal{Z}}{\leftrightarrow} \frac{1}{1 - a z^{-1}} \tag{69}$$

$$\delta(n-k) \overset{\mathcal{Z}}{\leftrightarrow} z^{-k} \tag{70}$$

Taking inverse z transform of (68) by using (69) and (70)

$$h(n) = \sum_i r(i)[p(i)]^n u(n) + \sum_j k(j)\delta(n-j) \tag{71}$$

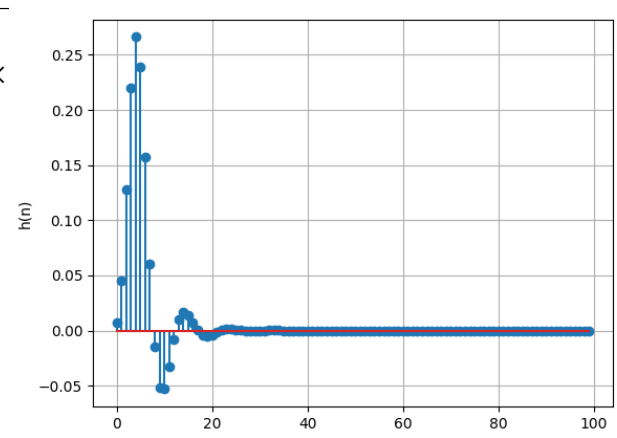

Fig. 12. h(n) of Audio Filter

Stability of h(n):

The below code computes the values of $r(i), p(i), k(i)$ and plots $h(n)$

```
https://github.com/Eshamankar/Audio−Filter/
    tree/main/codes/u.py
```

$r(i)$	$p(i)$	$k(i)$
$0.27794949 - 0.95005714j$	0.47186091+0.15595655j	0.04977686
$0.27794949 + 0.95005714j$	0.47186091-0.15595655j	–
$-0.2991509 + 0.15635781j$	0.60538131+0.48305248j	–
$-0.2991509 - 0.15635781j$	0.60538131-0.48305248j	–

TABLE 1
VALUES OF $r(i), p(i), k(i)$

According to (40)

$$H(z) = \sum_{n=0}^{\infty} h(n) z^{-n} \tag{72}$$

$$H(1) = \sum_{n=0}^{\infty} h(n) = \frac{\sum_{k=0}^{N} b(k)}{\sum_{k=0}^{M} a(k)} < \infty \tag{73}$$

As both $a(k)$ and $b(k)$ are finite length sequences they converge.
The below code plots Filter frequency response

```
https://github.com/Eshamankar/Audio−Filter/
    tree/main/codes/v.py
```

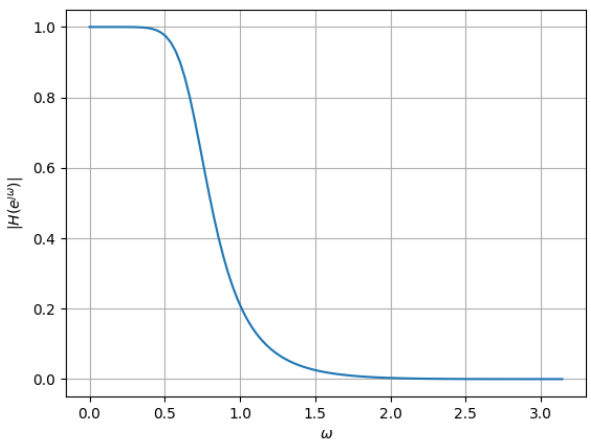

Fig. 13. Frequency Response of Audio Filter

VII.3 What is the sampling frequency of the input signal?
Solution: The Sampling Frequency is 48.0KHz

VII.4 What is type, order and cutoff-frequency of the above butterworth filter
Solution: The given butterworth filter is low-pass with order=4 and cutoff-frequency=5kHz.

VII.5 Modify the code with different input parameters and get the best possible output.
Solution: A better filtering was found on setting the order of the filter to be 5.