Gaurav
Singh

Assignment 4

1

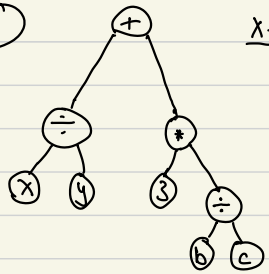

$x \div y + 3 \cdot b \div c$

2.

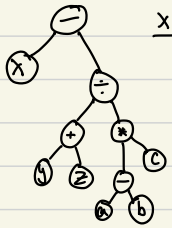

$xyz + ab - c \cdot \div -$

3

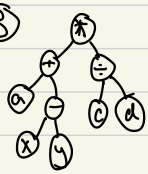

$\cdot + a - x\, y \div cd$

4

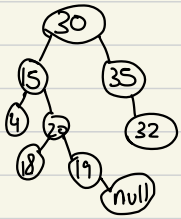

to_string