JEE 2023 Session-1 24th Jan to 1st Feb 2023

Application No	
Candidate Name	
Roll No	
Test Date	24/01/2023
Test Time	9:00 AM - 12:00 PM
Subject	B TECH

Section : **Physics Section A**

Q.1 From the photoelectric effect experiment, following observations are made. Identify which of these are correct.

A. The stopping potential depends only on the work function of the metal.
B. The saturation current increases as the intensity of incident light increases.
C. The maximum kinetic energy of a photo electron depends on the intensity of the incident light.
D. Photoelectric effect can be explained using wave theory of light.

Choose the correct answer from the options given below:

Options
1. A, B, D only
2. B, C only
3. B only
4. A, C, D only

Question Type : **MCQ**
Question ID : **7155051453**
Option 1 ID : **7155054370**
Option 2 ID : **7155054371**
Option 3 ID : **7155054369**
Option 4 ID : **7155054372**
Status : **Answered**
Chosen Option : **3**

Q.2 Given below are two statements :

Statement I : If the Brewster's angle for the light propagating from air to glass is θ_B, then the Brewster's angle for the light propagating from glass to air is $\frac{\pi}{2}-\theta_B$

Statement II : The Brewster's angle for the light propagating from glass to air is $\tan^{-1}(\mu_g)$ where μ_g is the refractive index of glass.

In the light of the above statements, choose the ***correct*** answer from the options given below:

Options
1. Statement I is true but Statement II is false
2. Both Statement I and Statement II are false
3. Both Statement I and Statement II are true
4. Statement I is false but Statement II is true

Question Type : **MCQ**
Question ID : **7155051454**
Option 1 ID : **7155054375**
Option 2 ID : **7155054374**
Option 3 ID : **7155054373**
Option 4 ID : **7155054376**
Status : **Not Answered**
Chosen Option : **--**

Q.3 Given below are two statements : one is labelled as **Assertion A** and the other is labelled as **Reason R**

Assertion A : Photodiodes are preferably operated in reverse bias condition for light intensity measurement.

Reason R : The current in the forward bias is more than the current in the reverse bias for a $p-n$ junction diode.

In the light of the above statements, choose the ***correct*** answer from the options given below:

Options
1. **A** is false but **R** is true
2. **A** is true but **R** is false
3. Both **A** and **R** are true but **R** is **NOT** the correct explanation of **A**
4. Both **A** and **R** are true and **R** is the correct explanation of **A**

Question Type : **MCQ**
Question ID : **7155051451**
Option 1 ID : **7155054364**
Option 2 ID : **7155054363**
Option 3 ID : **7155054362**
Option 4 ID : **7155054361**
Status : **Answered**
Chosen Option : **4**

Q.4 A circular loop of radius r is carrying current I A. The ratio of magnetic field at the center of circular loop and at a distance r from the center of the loop on its axis is:

Options
1. $1:3\sqrt{2}$
2. $2\sqrt{2}:1$
3. $1:\sqrt{2}$
4. $3\sqrt{2}:2$

Question Type : **MCQ**
Question ID : **7155051458**
Option 1 ID : **7155054389**
Option 2 ID : **7155054390**
Option 3 ID : **7155054391**
Option 4 ID : **7155054392**
Status : **Answered**
Chosen Option : **3**

Q.5 In $\overline{E}$ and $\overline{K}$ represent electric field and propagation vectors of the EM waves in vacuum, then magnetic field vector is given by:

(ω - angular frequency):

Options
1. $\overline{K}\times\overline{E}$
2. $\frac{1}{\omega}\left(\overline{K}\times\overline{E}\right)$
3. $\omega\left(\overline{K}\times\overline{E}\right)$
4. $\omega\left(\overline{E}\times\overline{K}\right)$

Question Type : **MCQ**
Question ID : **7155051455**
Option 1 ID : **7155054379**
Option 2 ID : **7155054380**
Option 3 ID : **7155054377**
Option 4 ID : **7155054378**
Status : **Answered**
Chosen Option : **3**

Q.6

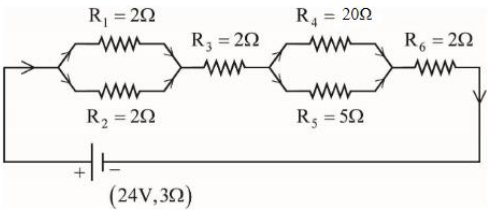

As shown in the figure, a network of resistors is connected to a battery of 24V with an internal resistance of 3Ω. The currents through the resistors R_4 and R_5 are I_4 and I_5 respectively. The values of I_4 and I_5 are:

Options

1. $I_4 = \frac{8}{5}$ A and $I_5 = \frac{2}{5}$ A
2. $I_4 = \frac{6}{5}$ A and $I_5 = \frac{24}{5}$ A
3. $I_4 = \frac{2}{5}$ A and $I_5 = \frac{8}{5}$ A
4. $I_4 = \frac{24}{5}$ A and $I_5 = \frac{6}{5}$ A

Question Type : **MCQ**
Question ID : **7155051459**
Option 1 ID : **7155054394**
Option 2 ID : **7155054395**
Option 3 ID : **7155054393**
Option 4 ID : **7155054396**
Status : **Answered**
Chosen Option : **3**

Q.7 If two charges q_1 and q_2 are separated with distance 'd' and placed in a medium of dielectric constant K. What will be the equivalent distance between charges in air for the same electrostatic force?

Options

1. $1 \cdot 5d\sqrt{k}$
2. $2d\sqrt{k}$
3. $d\sqrt{k}$
4. $k\sqrt{d}$

Question Type : **MCQ**
Question ID : **7155051460**
Option 1 ID : **7155054398**
Option 2 ID : **7155054399**
Option 3 ID : **7155054397**
Option 4 ID : **7155054400**
Status : **Answered**
Chosen Option : **1**

Q.8 The maximum vertical height to which a man can throw a ball is 136 m. The maximum horizontal distance upto which he can throw the same ball is:

Options
1. 192 m
2. 272 m
3. 136 m
4. 68 m

Question Type : **MCQ**
Question ID : **7155051443**
Option 1 ID : **7155054332**
Option 2 ID : **7155054331**
Option 3 ID : **7155054329**
Option 4 ID : **7155054330**
Status : **Not Answered**
Chosen Option : **--**

Q.9 Given below are two statements :

Statement I : The temperature of a gas is –73°C. When the gas is heated to 527°C, the root mean square speed of the molecules is doubled.

Statement II : The product of pressure and volume of an ideal gas will be equal to translational kinetic energy of the molecules.

In the light of the above statements, choose the ***correct*** answer from the options given below:

Options
1. Statement I is true but Statement II is false
2. Statement I is false but Statement II is true
3. Both Statement I and Statement II are true
4. Both Statement I and Statement II are false

Question Type : **MCQ**
Question ID : **7155051449**
Option 1 ID : **7155054355**
Option 2 ID : **7155054356**
Option 3 ID : **7155054353**
Option 4 ID : **7155054354**
Status : **Not Answered**
Chosen Option : **--**

Q.10

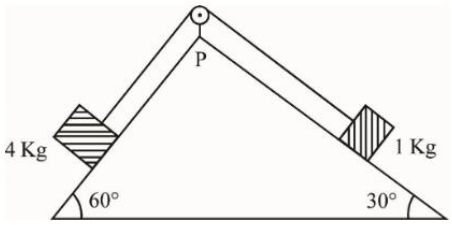

As per given figure, a weightless pulley P is attached on a double inclined frictionless surfaces. The tension in the string (massless) will be (if g = 10 m/s^2)

Options

1. $4\left(\sqrt{3}+1\right)N$
2. $\left(4\sqrt{3}+1\right)N$
3. $4\left(\sqrt{3}-1\right)N$
4. $\left(4\sqrt{3}-1\right)N$

Question Type : **MCQ**
Question ID : **7155051445**
Option 1 ID : **7155054339**
Option 2 ID : **7155054338**
Option 3 ID : **7155054340**
Option 4 ID : **7155054337**
Status : **Not Answered**
Chosen Option : **--**

Q.11 Consider the following radioactive decay process

$$^{218}_{84}A \xrightarrow{\alpha} A_1 \xrightarrow{\beta^-} A_2 \xrightarrow{\gamma} A_3 \xrightarrow{\alpha} A_4 \xrightarrow{\beta^+} A_5 \xrightarrow{\gamma} A_6$$

The mass number and the atomic number of A_6 are given by:

Options

1. 210 and 82
2. 210 and 80
3. 211 and 80
4. 210 and 84

Question Type : **MCQ**
Question ID : **7155051452**
Option 1 ID : **7155054365**
Option 2 ID : **7155054366**
Option 3 ID : **7155054368**
Option 4 ID : **7155054367**
Status : **Answered**
Chosen Option : **1**

Q.12 The weight of a body at the surface of earth is 18 N. The weight of the body at an altitude of 3200 km above the earth's surface is (given, radius of earth R_e = 6400 km):

Options
1. 9.8 N
2. 19.6 N
3. 4.9 N
4. 8 N

Question Type : **MCQ**
Question ID : **7155051446**
Option 1 ID : **7155054344**
Option 2 ID : **7155054342**
Option 3 ID : **7155054341**
Option 4 ID : **7155054343**
Status : **Not Answered**
Chosen Option : **--**

Q.13 A conducting circular loop of radius $\frac{10}{\sqrt{\pi}}$ cm is placed perpendicular to a uniform magnetic field of 0.5 T. The magnetic field is decreased to zero in 0.5 s at a steady rate. The induced emf in the circular loop at 0.25 s is:

Options
1. emf = 5 mV
2. emf = 10 mV
3. emf = 1 mV
4. emf = 100 mV

Question Type : **MCQ**
Question ID : **7155051456**
Option 1 ID : **7155054384**
Option 2 ID : **7155054383**
Option 3 ID : **7155054382**
Option 4 ID : **7155054381**
Status : **Answered**
Chosen Option : **1**

Q.14 Two long straight wires P and Q carrying equal current 10A each were kept parallel to each other at 5 cm distance. Magnitude of magnetic force experienced by 10 cm length of wire P is F_1. If distance between wires is halved and currents on them are doubled, force F_2 on 10 cm length of wire P will be:

Options
1. $\frac{F_1}{10}$
2. $\frac{F_1}{8}$
3. $10\ F_1$
4. $8\ F_1$

Question Type : **MCQ**
Question ID : **7155051457**
Option 1 ID : **7155054388**
Option 2 ID : **7155054387**
Option 3 ID : **7155054386**
Option 4 ID : **7155054385**
Status : **Not Answered**
Chosen Option : **--**

Q.15 Given below are two statements :

Statement I: An elevator can go up or down with uniform speed when its weight is balanced with the tension of its cable.

Statement II: Force exerted by the floor of an elevator on the foot of a person standing on it is more than his/her weight when the elevator goes down with increasing speed.

In the light of the above statements, choose the ***correct*** answer from the options given below:

Options
1. Statement I is false but Statement II is true
2. Statement I is true but Statement II is false
3. Both Statement I and Statement II are true
4. Both Statement I and Statement II are false

Question Type : **MCQ**
Question ID : **7155051444**
Option 1 ID : **7155054336**
Option 2 ID : **7155054335**
Option 3 ID : **7155054333**
Option 4 ID : **7155054334**
Status : **Answered**
Chosen Option : **3**

Q.16

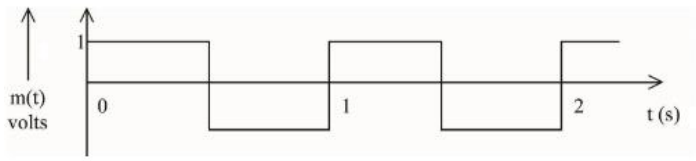

A modulating signal is a square wave, as shown in the figure.

If the carrier wave is given as $c(t) = 2 \sin(8\pi t)$ volts, the modulation index is:

Options
1. $\frac{1}{4}$
2. 1
3. $\frac{1}{2}$
4. $\frac{1}{3}$

Question Type : **MCQ**
Question ID : **7155051450**
Option 1 ID : **7155054357**
Option 2 ID : **7155054358**
Option 3 ID : **7155054359**
Option 4 ID : **7155054360**
Status : **Not Answered**
Chosen Option : **--**

Q.17 A travelling wave is described by the equation

$y(x, t) = [0.05 \sin (8x - 4t)]$ m

The velocity of the wave is : [all the quantities are in SI unit]

Options
1. $0.5\ ms^{-1}$
2. $2\ ms^{-1}$
3. $8\ ms^{-1}$
4. $4\ ms^{-1}$

Question Type : **MCQ**
Question ID : **7155051442**
Option 1 ID : **7155054327**
Option 2 ID : **7155054328**
Option 3 ID : **7155054325**
Option 4 ID : **7155054326**
Status : **Answered**
Chosen Option : **2**

Q.18 A 100 m long wire having cross-sectional area $6.25 \times 10^{-4}\ m^2$ and Young's modulus is $10^{10}\ Nm^{-2}$ is subjected to a load of 250 N, then the elongation in the wire will be:

Options
1. 6.25×10^{-6} m
2. 6.25×10^{-3} m
3. 4×10^{-3} m
4. 4×10^{-4} m

Question Type : **MCQ**
Question ID : **7155051447**
Option 1 ID : **7155054345**
Option 2 ID : **7155054346**
Option 3 ID : **7155054348**
Option 4 ID : **7155054347**
Status : **Answered**
Chosen Option : **1**

Q.19 1 g of a liquid is converted to vapour at 3×10^5 Pa pressure . If 10% of the heat supplied is used for increasing the volume by 1600 cm^3 during this phase change, then the increase in internal energy in the process will be:

Options
1. $4{\cdot}32 \times 10^8$ J
2. 4800 J
3. 4320 J
4. 432000 J

Question Type : **MCQ**
Question ID : **7155051448**
Option 1 ID : **7155054351**
Option 2 ID : **7155054349**
Option 3 ID : **7155054352**
Option 4 ID : **7155054350**
Status : **Not Answered**
Chosen Option : **--**

Q.20 Match List I with List II

LIST I		LIST II	
A.	Planck's constant (h)	I.	$[M^1 L^2 T^{-2}]$
B.	Stopping potential (Vs)	II.	$[M^1 L^1 T^{-1}]$
C.	Work function (Ø)	III.	$[M^1 L^2 T^{-1}]$
D.	Momentum (p)	IV.	$[M^1 L^2 T^{-3} A^{-1}]$

Choose the correct answer from the options given below:

Options
1. A-III, B-IV, C-I, D-II
2. A-I, B-III, C-IV, D-II
3. A-II, B-IV, C-III, D-I
4. A-III, B-I, C-II, D-IV

Question Type : **MCQ**
Question ID : **7155051441**
Option 1 ID : **7155054324**
Option 2 ID : **7155054321**
Option 3 ID : **7155054322**
Option 4 ID : **7155054323**
Status : **Answered**
Chosen Option : **1**

Section : **Physics Section B**

Q.21

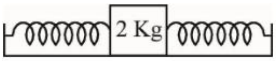

A block of a mass 2 kg is attached with two identical springs of spring constant 20 N/m each. The block is placed on a frictionless surface and the ends of the springs are attached to rigid supports (see figure). When the mass is displaced from its equilibrium position, it executes a simple harmonic motion. The time period of oscillation is $\frac{\pi}{\sqrt{x}}$ in SI unit. The value of x is _____.

Given Answer : --

Question Type : **SA**
Question ID : **7155051461**
Status : **Not Answered**

Q.22

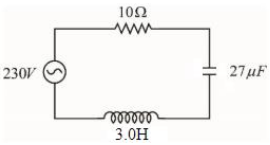

In the circuit shown in the figure, the ratio of the quality factor and the band width is _____ s.

Given Answer : --

Question Type : **SA**
Question ID : **7155051468**
Status : **Not Answered**

Q.23 Vectors $a\hat{i}+b\hat{j}+\hat{k}$ and $2\hat{i}-3\hat{j}+4\hat{k}$ are perpendicular to each other when $3a+2b=7$, the ratio of a to b is $\frac{x}{2}$ The value of x is _____.

Given Answer : **13**

Question Type : **SA**
Question ID : **7155051462**
Status : **Answered**

Q.24 A hole is drilled in a metal sheet. At 27°C, the diameter of hole is 5 cm. When the sheet is heated to 177°C, the change in the diameter of hole is $d \times 10^{-3}$ cm. The value of d will be _____ if coefficient of linear expansion of the metal is 1.6×10^{-5} /°C.

Given Answer : **12.05**

Question Type : **SA**
Question ID : **7155051465**
Status : **Answered**

Q.25 Assume that protons and neutrons have equal masses. Mass of a nucleon is 1.6×10^{-27} kg and radius of nucleus is $1.5 \times 10^{-15} A^{1/3}$ m. The approximate ratio of the nuclear density and water density is $n \times 10^{13}$. The value of n is _____.

Given Answer : **--**

Question Type : **SA**
Question ID : **7155051466**
Status : **Not Answered**

Q.26 A spherical body of mass 2 kg starting from rest acquires a kinetic energy of 10000 J at the end of 5th second. The force acted on the body is _____ N.

Given Answer : **40**

Question Type : **SA**
Question ID : **7155051463**
Status : **Answered**

Q.27

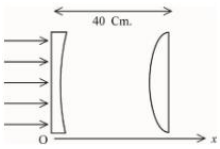

As shown in the figure, a combination of a thin plano concave lens and a thin plano convex lens is used to image an object placed at infinity. The radius of curvature of both the lenses is 30 cm and refraction index of the material for both the lenses is 1.75. Both the lenses are placed at distance of 40 cm from each other. Due to the combination, the image of the object is formed at distance x = _____ cm, from concave lens.

Given Answer : **25**

Question Type : **SA**
Question ID : **7155051467**
Status : **Answered**

Q.28

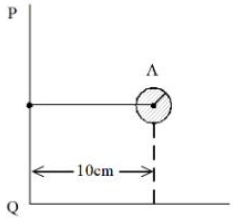

Solid sphere A is rotating about an axis PQ. If the radius of the sphere is 5 cm then its radius of gyration about PQ will be $\sqrt{x}\ cm$. The value of x is _____.

Given Answer : --

Question Type : **SA**
Question ID : **7155051464**
Status : **Not Answered**

Q.29 A stream of a positively charged particles having $\frac{q}{m} = 2\times10^{11}\frac{C}{kg}$ and velocity $\vec{v}_0 = 3\times10^{7}\hat{i}\ m/s$ is deflected by an electric field $1.8\hat{j}$ kV/m. The electric field exists in a region of 10 cm along x direction. Due to the electric field, the deflection of the charge particles in the y direction is _____ mm.

Given Answer : --

Question Type : **SA**
Question ID : **7155051470**
Status : **Not Answered**

Q.30 A hollow cylindrical conductor has length of 3.14 m, while its inner and outer diameters are 4 mm and 8 mm respectively. The resistance of the conductor is $n \times 10^{-3}\Omega$.
If the resistivity of the material is $2.4 \times 10^{-8}\Omega$m. The value of n is _____.

Given Answer : **0.05**

Question Type : **SA**
Question ID : **7155051469**
Status : **Answered**

Section : **Chemistry Section A**

Q.31 The magnetic moment of a transition metal compound has been calculated to be 3.87 B.M. The metal ion is

Options
1. V^{2+}
2. Ti^{2+}
3. Cr^{2+}
4. Mn^{2+}

Question Type : **MCQ**
Question ID : **7155051480**
Option 1 ID : **7155054448**
Option 2 ID : **7155054447**
Option 3 ID : **7155054449**
Option 4 ID : **7155054450**
Status : **Answered**
Chosen Option : **2**

Q.32 **Assertion A :** Hydrolysis of an alkyl chloride is a slow reaction but in the presence of NaI, the rate of the hydrolysis increases.

Reason R : I^- is a good nucleophile as well as a good leaving group.

In the light of the above statements, choose the **correct** answer from the options given below

Options
1. **A** is true but **R** is false
2. Both **A** and **R** are true but **R** is **NOT** the correct explanation of **A**
3. **A** is false but **R** is true
4. Both **A** and **R** are true and **R** is the correct explanation of **A**

Question Type : **MCQ**
Question ID : **7155051485**
Option 1 ID : **7155054469**
Option 2 ID : **7155054468**
Option 3 ID : **7155054470**
Option 4 ID : **7155054467**
Status : **Answered**
Chosen Option : **3**

Q.33

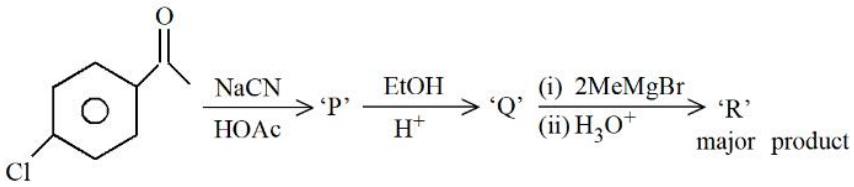

'R' formed in the following sequence of reactions is :

Options

1. 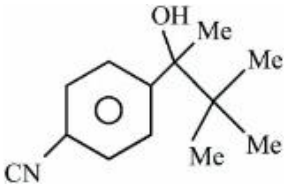

2. 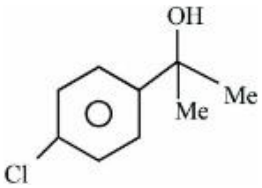

3. 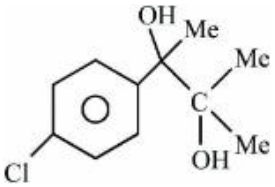

4. 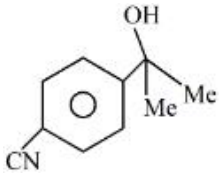

Question Type : **MCQ**
Question ID : **7155051488**
Option 1 ID : **7155054482**
Option 2 ID : **7155054481**
Option 3 ID : **7155054479**
Option 4 ID : **7155054480**
Status : **Answered**
Chosen Option : **4**

Q.34 **Statement I :** For colloidal particles, the values of colligative properties are of small order as compared to values shown by true solutions at same concentration.

Statement II : For colloidal particles, the potential difference between the fixed layer and the diffused layer of same charges is called the electrokinetic potential or zeta potential.
In the light of the above statements, choose the correct answer from the options given below

Options
1. Both Statement I and Statement II are false
2. Statement I is true but Statement II is false
3. Statement I is false but Statement II is true
4. Both Statement I and Statement II are true

Question Type : **MCQ**
Question ID : **7155051473**
Option 1 ID : **7155054420**
Option 2 ID : **7155054421**
Option 3 ID : **7155054422**
Option 4 ID : **7155054419**
Status : **Not Answered**
Chosen Option : **--**

Q.35

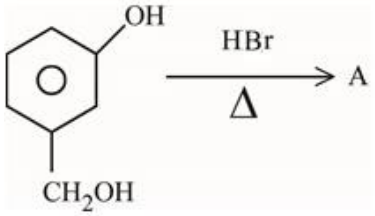

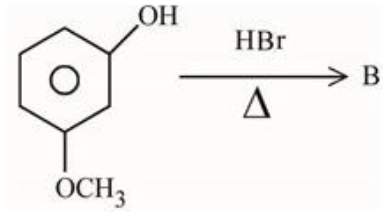

'A' and 'B' formed in the following set of reactions are:

Options

1. A = 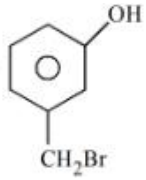

, B = 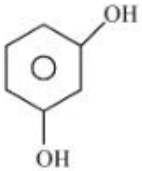

2. A = 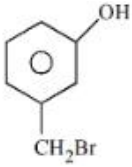

, B = 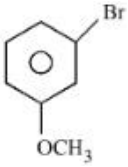

3. A = 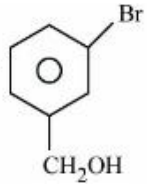

, B = 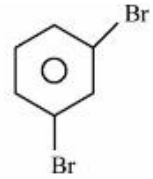

4. A = 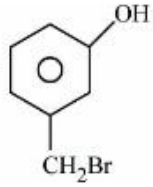

, B = 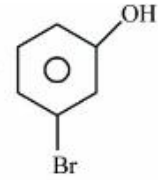

Question Type : **MCQ**
Question ID : **7155051486**
Option 1 ID : **7155054471**
Option 2 ID : **7155054474**
Option 3 ID : **7155054473**
Option 4 ID : **7155054472**
Status : **Answered**
Chosen Option : **1**

Q.36 Given below are two statements:
Statement I : Noradrenaline is a neurotransmitter.
Statement II : Low level of noradrenaline is not the cause of depression in human.
In the light of the above statements, choose the correct answer from the options given below

Options
1. Statement I is correct but Statement II is incorrect
2. Both Statement I and Statement II are incorrect
3. Both Statement I and Statement II are correct
4. Statement I is incorrect but Statement II is correct

Question Type : **MCQ**
Question ID : **7155051490**
Option 1 ID : **7155054489**
Option 2 ID : **7155054488**
Option 3 ID : **7155054487**
Option 4 ID : **7155054490**
Status : **Answered**
Chosen Option : **1**

Q.37 Reaction of BeO with ammonia and hydrogen fluoride gives A which on thermal decomposition gives BeF_2 and NH_4F. What is 'A' ?

Options
1. $(NH_4)BeF_3$
2. $(NH_4)Be_2F_5$
3. H_3NBeF_3
4. $(NH_4)_2BeF_4$

Question Type : **MCQ**
Question ID : **7155051477**
Option 1 ID : **7155054435**
Option 2 ID : **7155054438**
Option 3 ID : **7155054437**
Option 4 ID : **7155054436**
Status : **Answered**
Chosen Option : **1**

Q.38 Order of Covalent bond;

A. KF > KI ; LiF > KF
B. KF < KI ; LiF > KF
C. $SnCl_4 > SnCl_2$; CuCl > NaCl
D. LiF > KF ; CuCl < NaCl
E. KF < KI ; CuCl > NaCl

Choose the correct answer from the options given below:

Options
1. B, C, E only
2. C, E only
3. B, C only
4. A, B only

Question Type : **MCQ**
Question ID : **7155051471**
Option 1 ID : **7155054414**
Option 2 ID : **7155054413**
Option 3 ID : **7155054412**
Option 4 ID : **7155054411**
Status : **Answered**
Chosen Option : **3**

Q.39 Which of the following is true about freons?

Options
1. All radicals are called freons
2. These are chlorofluorocarbon compounds
3. These are radicals of chlorine and chlorine monoxide
4. These are chemicals causing skin cancer

Question Type : **MCQ**
Question ID : **7155051481**
Option 1 ID : **7155054454**
Option 2 ID : **7155054451**
Option 3 ID : **7155054452**
Option 4 ID : **7155054453**
Status : **Answered**
Chosen Option : **2**

Q.40 An ammoniacal metal salt solution gives a brilliant red precipitate on addition of dimethylglyoxime. The metal ion is:

Options
1. Cu^{2+}
2. Fe^{2+}
3. Ni^{2+}
4. Co^{2+}

Question Type : **MCQ**
Question ID : **7155051489**
Option 1 ID : **7155054486**
Option 2 ID : **7155054483**
Option 3 ID : **7155054485**
Option 4 ID : **7155054484**
Status : **Answered**
Chosen Option : **4**

Q.41 Which of the Phosphorus oxoacid can create silver mirror from $AgNO_3$ solution?

Options
1. $H_4P_2O_5$
2. $H_4P_2O_7$
3. $(HPO_3)_n$
4. $H_4P_2O_6$

Question Type : **MCQ**
Question ID : **7155051479**
Option 1 ID : **7155054443**
Option 2 ID : **7155054446**
Option 3 ID : **7155054444**
Option 4 ID : **7155054445**
Status : **Not Answered**
Chosen Option : **--**

Q.42 Match List I with List II

LIST I		LIST II	
A.	Chlorophyll	I.	Na_2CO_3
B.	Soda ash	II.	$CaSO_4$
C.	Dentistry, Ornamental work	III.	Mg^{2+}
D.	Used in white washing	IV.	$Ca(OH)_2$

Choose the correct answer from the options given below:

Options
1. A-III, B-IV, C-I, D-II
2. A-II, B-III, C-IV, D-I
3. A-III, B-I, C-II, D-IV
4. A-II, B-I, C-III, D-IV

Question Type : **MCQ**
Question ID : **7155051478**
Option 1 ID : **7155054441**
Option 2 ID : **7155054440**
Option 3 ID : **7155054442**
Option 4 ID : **7155054439**
Status : **Answered**
Chosen Option : **1**

Q.43 Increasing order of stability of the resonance structures is:

A. 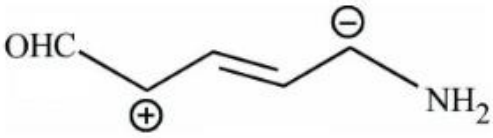

B. 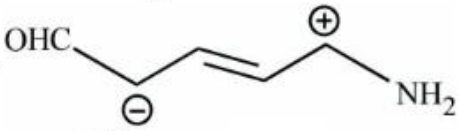

C. 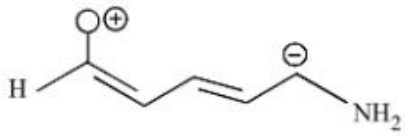

D. 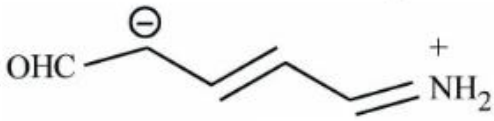

Choose the correct answer from the options given below:

Options
1. C, D, B, A
2. D, C, A, B
3. D, C, B, A
4. C, D, A, B

Question Type : **MCQ**
Question ID : **7155051483**
Option 1 ID : **7155054460**
Option 2 ID : **7155054462**
Option 3 ID : **7155054459**
Option 4 ID : **7155054461**
Status : **Not Answered**
Chosen Option : **--**

Q.44 Match List I with List II

LIST I		LIST II	
A.	Reverberatory furnace	I.	Pig Iron
B.	Electrolytic cell	II.	Aluminum
C.	Blast furnace	III.	Silicon
D.	Zone Refining furnace	IV.	Copper

Choose the correct answer from the options given below:

Options
1. A-I, B-IV, C-II, D-III
2. A-I, B-III, C-II, D-IV
3. A-IV, B-II, C-I, D-III
4. A-III, B-IV, C-I, D-II

Question Type : **MCQ**
Question ID : **7155051475**
Option 1 ID : **7155054428**
Option 2 ID : **7155054429**
Option 3 ID : **7155054427**
Option 4 ID : **7155054430**
Status : **Answered**
Chosen Option : **1**

Q.45

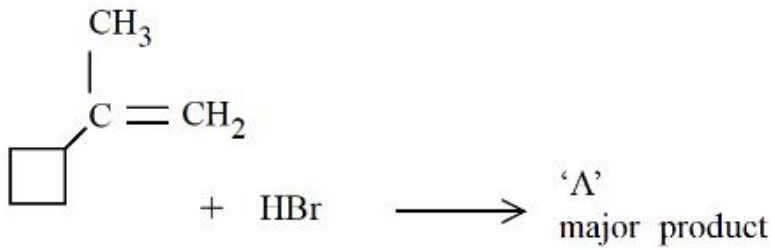

In the following given reaction, 'A' is

Options

1. 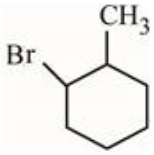

2. 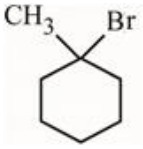

3. 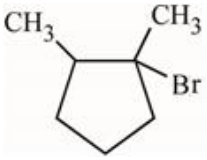

4. 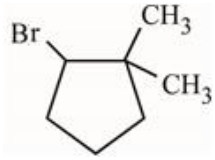

Question Type : **MCQ**
Question ID : **7155051484**
Option 1 ID : **7155054463**
Option 2 ID : **7155054464**
Option 3 ID : **7155054466**
Option 4 ID : **7155054465**
Status : **Answered**
Chosen Option : **2**

Q.46 Decreasing order of the hydrogen bonding in following forms of water is correctly represented by

A. Liquid water
B. Ice
C. Impure water

Choose the correct answer from the options given below:

Options
1. $A > B > C$
2. $C > B > A$
3. $A = B > C$
4. $B > A > C$

Question Type : **MCQ**
Question ID : **7155051476**
Option 1 ID : **7155054431**
Option 2 ID : **7155054433**
Option 3 ID : **7155054434**
Option 4 ID : **7155054432**
Status : **Answered**
Chosen Option : **4**

Q.47 The primary and secondary valencies of cobalt respectively in $[Co(NH_3)_5Cl]Cl_2$ are:

Options
1. 3 and 5
2. 2 and 8
3. 3 and 6
4. 2 and 6

Question Type : **MCQ**
Question ID : **7155051482**
Option 1 ID : **7155054456**
Option 2 ID : **7155054457**
Option 3 ID : **7155054458**
Option 4 ID : **7155054455**
Status : **Answered**
Chosen Option : **1**

Q.48

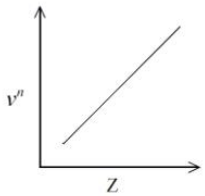

It is observed that characteristic X-ray spectra of elements show regularity. When frequency to the power "n" i.e. ν^n of X-rays emitted is plotted against atomic number "Z", following graph is obtained.

The value of "n" is

Options
1. 2
2. $\frac{1}{2}$
3. 3
4. 1

Question Type : **MCQ**
Question ID : **7155051474**
Option 1 ID : **7155054424**
Option 2 ID : **7155054426**
Option 3 ID : **7155054425**
Option 4 ID : **7155054423**
Status : **Answered**
Chosen Option : **2**

Q.49 In the depression of freezing point experiment

A. Vapour pressure of the solution is less than that of pure solvent
B. Vapour pressure of the solution is more than that of pure solvent
C. Only solute molecules solidify at the freezing point
D. Only solvent molecules solidify at the freezing point

Choose the most appropriate answer from the options given below:

Options
1. A and D only
2. A and C only
3. A only
4. B and C only

Question Type : **MCQ**
Question ID : **7155051472**
Option 1 ID : **7155054418**
Option 2 ID : **7155054416**
Option 3 ID : **7155054415**
Option 4 ID : **7155054417**
Status : **Answered**
Chosen Option : **3**

Q.50

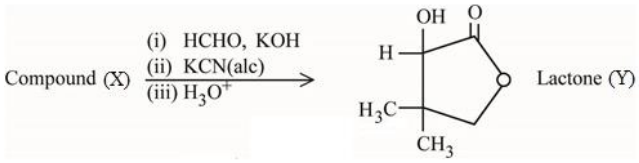

Compound (X) undergoes following sequence of reactions to give the Lactone (Y).

Compound (X) is

Options
1. 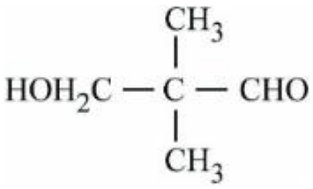
2. 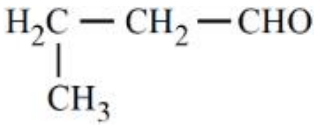
3. 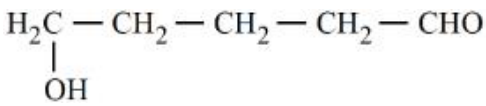
4. 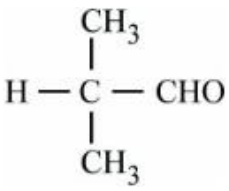

Question Type : **MCQ**
Question ID : **7155051487**
Option 1 ID : **7155054475**
Option 2 ID : **7155054478**
Option 3 ID : **7155054476**
Option 4 ID : **7155054477**
Status : **Not Answered**
Chosen Option : **--**

Section : **Chemistry Section B**

Q.51

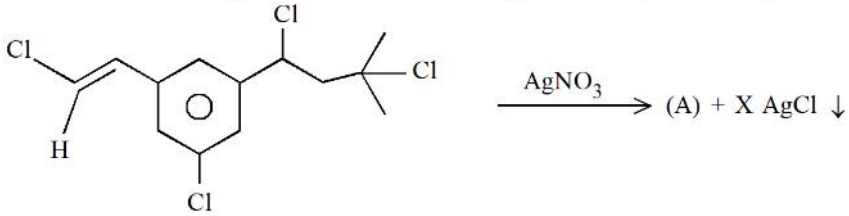

Number of moles of AgCl formed in the following reaction is _____

Given Answer : --

Question Type : **SA**
Question ID : **7155051500**
Status : **Not Answered**

Q.52 5 g of NaOH was dissolved in deionized water to prepare a 450 mL stock solution. What volume (in mL) of this solution would be required to prepare 500 mL of 0.1 M solution? _____

Given: Molar Mass of Na, O and H is 23, 16 and 1 g mol^{-1} respectively

Given Answer : --

Question Type : **SA**
Question ID : **7155051491**
Status : **Not Answered**

Q.53 The number of correct statement/s from the following is _____

A. Larger the activation energy, smaller is the value of the rate constant.
B. The higher is the activation energy, higher is the value of the temperature coefficient.
C. At lower temperatures, increase in temperature causes more change in the value of k than at higher temperature
D. A plot of ln k vs $\frac{1}{T}$ is a straight line with slope equal to $-\frac{E_a}{R}$

Given Answer : **2**

Question Type : **SA**
Question ID : **7155051497**
Status : **Answered**

Q.54 At 298 K, a 1 litre solution containing 10 mmol of $Cr_2O_7^{2-}$ and 100 mmol of Cr^{3+} shows a pH of 3.0.

Given: $Cr_2O_7^{2-} \rightarrow Cr^{3+}$; $E^\circ = 1.330V$

and $\frac{2.303\ RT}{F} = 0.059$ V

The potential for the half cell reaction is $x \times 10^{-3}$ V. The value of x is _____

Given Answer : --

Question Type : **SA**
Question ID : **7155051496**
Status : **Not Answered**

Q.55

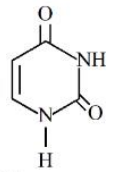

Uracil is a base present in RNA with the following structure. % of N in uracil is _____

Given :

Molar mass N = 14 g mol^{-1}

O = 16 g mol^{-1}

C = 12 g mol^{-1}

H = 1 g mol^{-1}

Given Answer : **25**

Question Type : **SA**
Question ID : **7155051499**
Status : **Answered**

Q.56 The dissociation constant of acetic acid is $x \times 10^{-5}$. When 25 mL of 0.2 M CH_3COONa solution is mixed with 25 mL of 0.02 M CH_3COOH solution, the pH of the resultant solution is found to be equal to 5. The value of x is _____

Given Answer : **--**

Question Type : **SA**
Question ID : **7155051495**
Status : **Not Answered**

Q.57 For independent processes at 300 K

Process	ΔH/kJ mol^{-1}	ΔS/J K^{-1}
A	−25	−80
B	−22	40
C	25	−50
D	22	20

The number of non-spontaneous processes from the following is _____

Given Answer : **2**

Question Type : **SA**
Question ID : **7155051494**
Status : **Answered**

Q.58 When $Fe_{0.93}O$ is heated in presence of oxygen, it converts to Fe_2O_3. The number of **correct** statement/s from the following is _____

A. The equivalent weight of $Fe_{0.93}O$ is $\frac{\text{Molecular weight}}{0.79}$

B. The number of moles of Fe^{2+} and Fe^{3+} in 1 mole of $Fe_{0.93}O$ is 0.79 and 0.14 respectively

C. $Fe_{0.93}O$ is metal deficient with lattice comprising of cubic closed packed arrangement of O^{2-} ions

D. The % composition of Fe^{2+} and Fe^{3+} in $Fe_{0.93}O$ is 85% and 15% respectively

Given Answer : **--**

Question Type : **SA**
Question ID : **7155051492**
Status : **Not Answered**

Q.59 If wavelength of the first line of the Paschen series of hydrogen atom is 720 nm, then the wavelength of the second line of this series is _____ nm. (Nearest integer)

Given Answer : **5832**

Question Type : **SA**
Question ID : **7155051493**
Status : **Answered**

Q.60 The d-electronic configuration of $[CoCl_4]^{2-}$ in tetrahedral crystal field is $e^m t_2^n$. Sum of "m" and "number of unpaired electrons" is _____

Given Answer : **4**

Question Type : **SA**
Question ID : **7155051498**
Status : **Answered**

Section : **Mathematics Section A**

Q.61 The value of $\sum_{r=0}^{22} {}^{22}C_r \, {}^{23}C_r$ is

Options
1. ${}^{44}C_{23}$
2. ${}^{44}C_{22}$
3. ${}^{45}C_{23}$
4. ${}^{45}C_{24}$

Question Type : **MCQ**
Question ID : **7155051509**
Option 1 ID : **7155054534**
Option 2 ID : **7155054533**
Option 3 ID : **7155054535**
Option 4 ID : **7155054536**
Status : **Answered**
Chosen Option : **3**

Q.62 Let $f(x) = \begin{cases} x^2 \sin\left(\frac{1}{x}\right) & , x \neq 0 \\ 0 & , x = 0 \end{cases}$

Then at $x = 0$

Options
1. f' is continuous but not differentiable
2. f and f' both are continuous
3. f is continuous but f' is not continuous
4. f is continuous but not differentiable

Question Type : **MCQ**
Question ID : **7155051513**
Option 1 ID : **7155054550**
Option 2 ID : **7155054551**
Option 3 ID : **7155054552**
Option 4 ID : **7155054549**
Status : **Answered**
Chosen Option : **3**

Q.63 Let $y = y(x)$ be the solution of the differential equation $x^3\, dy + (xy - 1)\, dx = 0, x > 0,$

$y\left(\frac{1}{2}\right) = 3 - e$. Then y (1) is equal to

Options
1. e
2. 1
3. $2 - e$
4. 3

Question Type : **MCQ**
Question ID : **7155051508**
Option 1 ID : **7155054530**
Option 2 ID : **7155054532**
Option 3 ID : **7155054529**
Option 4 ID : **7155054531**
Status : **Not Answered**
Chosen Option : **--**

Q.64 The compound statement $(\sim(P \wedge Q)) \vee ((\sim P) \wedge Q) \Rightarrow ((\sim P) \wedge (\sim Q))$ is equivalent to

Options
1. $(\sim Q) \vee P$
2. $((\sim P) \vee Q) \wedge ((\sim Q) \vee P)$
3. $(\sim P) \vee Q$
4. $((\sim P) \vee Q) \wedge (\sim Q)$

Question Type : **MCQ**
Question ID : **7155051520**
Option 1 ID : **7155054579**
Option 2 ID : **7155054580**
Option 3 ID : **7155054578**
Option 4 ID : **7155054577**
Status : **Not Answered**
Chosen Option : **--**

Q.65 Let α be a root of the equation $(a - c)\, x^2 + (b - a)\, x + (c - b) = 0$

where a, b, c are distinct real numbers such that the matrix $\begin{bmatrix} \alpha^2 & \alpha & 1 \\ 1 & 1 & 1 \\ a & b & c \end{bmatrix}$

is singular. Then, the value of $\frac{(a-c)^2}{(b-a)(c-b)} + \frac{(b-a)^2}{(a-c)(c-b)} + \frac{(c-b)^2}{(a-c)(b-a)}$ is

Options
1. 9
2. 3
3. 6
4. 12

Question Type : **MCQ**
Question ID : **7155051506**
Option 1 ID : **7155054523**
Option 2 ID : **7155054521**
Option 3 ID : **7155054522**
Option 4 ID : **7155054524**
Status : **Not Answered**
Chosen Option : **--**

Q.66 The relation $R = \{(a,b): \gcd(a,b) = 1, 2a \neq b, a, b \in \mathbb{Z}\}$ is :

Options
1. reflexive but not symmetric
2. neither symmetric nor transitive
3. symmetric but not transitive
4. transitive but not reflexive

Question Type : **MCQ**
Question ID : **7155051502**
Option 1 ID : **7155054505**
Option 2 ID : **7155054508**
Option 3 ID : **7155054506**
Option 4 ID : **7155054507**
Status : **Answered**
Chosen Option : **2**

Q.67 Let Ω be the sample space and $A \subseteq \Omega$ be an event.

Given below are two statements :

(S1) : If $P(A) = 0$, then $A = \emptyset$

(S2) : If $P(A) = 1$, then $A = \Omega$

Then

Options
1. both (S1) and (S2) are false
2. only (S1) is true
3. both (S1) and (S2) are true
4. only (S2) is true

Question Type : **MCQ**
Question ID : **7155051519**
Option 1 ID : **7155054574**
Option 2 ID : **7155054575**
Option 3 ID : **7155054573**
Option 4 ID : **7155054576**
Status : **Not Answered**
Chosen Option : **--**

Q.68 The distance of the point (7, –3, –4) from the plane passing through the points (2, –3, 1), (–1, 1, –2) and (3, –4, 2) is :

Options
1. $4\sqrt{2}$
2. 5
3. $5\sqrt{2}$
4. 4

Question Type : **MCQ**
Question ID : **7155051511**
Option 1 ID : **7155054543**
Option 2 ID : **7155054542**
Option 3 ID : **7155054544**
Option 4 ID : **7155054541**
Status : **Not Answered**
Chosen Option : **--**

Q.69 The distance of the point $(-1, 9, -16)$ from the plane $2x + 3y - z = 5$ measured parallel to the line $\frac{x+4}{3} = \frac{2-y}{4} = \frac{z-3}{12}$ is

Options
1. $20\sqrt{2}$
2. 31
3. 26
4. $13\sqrt{2}$

Question Type : **MCQ**
Question ID : **7155051516**
Option 1 ID : **7155054562**
Option 2 ID : **7155054564**
Option 3 ID : **7155054563**
Option 4 ID : **7155054561**
Status : **Not Answered**
Chosen Option : **--**

Q.70 Let $\vec{u} = \hat{i} - \hat{j} - 2\hat{k}, \vec{v} = 2\hat{i} + \hat{j} - \hat{k}, \vec{v} \cdot \vec{w} = 2$ and $\vec{v} \times \vec{w} = \vec{u} + \lambda \vec{v}$. Then $\vec{u} \cdot \vec{w}$ is equal to

Options
1. $\frac{3}{2}$
2. 1
3. $-\frac{2}{3}$
4. 2

Question Type : **MCQ**
Question ID : **7155051517**
Option 1 ID : **7155054567**
Option 2 ID : **7155054566**
Option 3 ID : **7155054565**
Option 4 ID : **7155054568**
Status : **Answered**
Chosen Option : **4**

Q.71 Let PQR be a triangle. The points A, B and C are on the sides QR, RP and PQ respectively such that $\frac{QA}{AR} = \frac{RB}{BP} = \frac{PC}{CQ} = \frac{1}{2}$. Then $\frac{Area(\Delta PQR)}{Area(\Delta ABC)}$ is equal to

Options
1. 4
2. 2
3. $\frac{5}{2}$
4. 3

Question Type : **MCQ**
Question ID : **7155051518**
Option 1 ID : **7155054572**
Option 2 ID : **7155054569**
Option 3 ID : **7155054570**
Option 4 ID : **7155054571**
Status : **Answered**
Chosen Option : **4**

Q.72 The equation $x^2 - 4x + [x] + 3 = x[x]$, where $[x]$ denotes the greatest integer function, has :

Options
1. a unique solution in $(-\infty, \infty)$
2. exactly two solutions in $(-\infty, \infty)$
3. a unique solution in $(-\infty, 1)$
4. no solution

Question Type : **MCQ**
Question ID : **7155051501**
Option 1 ID : **7155054502**
Option 2 ID : **7155054501**
Option 3 ID : **7155054503**
Option 4 ID : **7155054504**
Status : **Not Answered**
Chosen Option : **--**

Q.73 Let N denote the number that turns up when a fair die is rolled. If the probability that the system of equations

$x + y + z = 1$

$2x + Ny + 2z = 2$

$3x + 3y + Nz = 3$

has unique solution is $\frac{k}{6}$, then the sum of value of k and all possible values of N is

Options
1. 21
2. 19
3. 18
4. 20

Question Type : **MCQ**
Question ID : **7155051504**
Option 1 ID : **7155054513**
Option 2 ID : **7155054515**
Option 3 ID : **7155054514**
Option 4 ID : **7155054516**
Status : **Answered**
Chosen Option : **1**

Q.74 $\tan^{-1}\left(\frac{1+\sqrt{3}}{3+\sqrt{3}}\right)+\sec^{-1}\left(\sqrt{\frac{8+4\sqrt{3}}{6+3\sqrt{3}}}\right)$ is equal to :

Options
1. $\frac{\pi}{3}$
2. $\frac{\pi}{6}$
3. $\frac{\pi}{4}$
4. $\frac{\pi}{2}$

Question Type : **MCQ**
Question ID : **7155051507**
Option 1 ID : **7155054526**
Option 2 ID : **7155054528**
Option 3 ID : **7155054527**
Option 4 ID : **7155054525**
Status : **Answered**
Chosen Option : **1**

Q.75 If A and B are two non-zero n × n matrics such that $A^2 + B = A^2 B$, then

Options
1. $A^2B = BA^2$
2. $AB = I$
3. $A^2B = I$
4. $A^2 = I$ or $B = I$

Question Type : **MCQ**
Question ID : **7155051505**
Option 1 ID : **7155054519**
Option 2 ID : **7155054520**
Option 3 ID : **7155054517**
Option 4 ID : **7155054518**
Status : **Not Answered**
Chosen Option : **--**

Q.76 The area enclosed by the curves $y^2 + 4x = 4$ and $y - 2x = 2$ is :

Options
1. $\frac{25}{3}$
2. $\frac{22}{3}$
3. $\frac{23}{3}$
4. 9

Question Type : **MCQ**
Question ID : **7155051515**
Option 1 ID : **7155054560**
Option 2 ID : **7155054557**
Option 3 ID : **7155054558**
Option 4 ID : **7155054559**
Status : **Not Answered**
Chosen Option : **--**

Q.77 Let a tangent to the curve $y^2 = 24x$ meet the curve $xy = 2$ at the points A and B. Then the mid points of such line segments AB lie on a parabola with the

Options
1. directrix $4x = -3$
2. length of latus rectum $\frac{3}{2}$
3. directrix $4x = 3$
4. length of latus rectum 2

Question Type : **MCQ**
Question ID : **7155051510**
Option 1 ID : **7155054537**
Option 2 ID : **7155054539**
Option 3 ID : **7155054538**
Option 4 ID : **7155054540**
Status : **Answered**
Chosen Option : **2**

Q.78 $\lim_{t\to 0}\left(1^{\frac{1}{\sin^2 t}}+2^{\frac{1}{\sin^2 t}}+\ldots+n^{\frac{1}{\sin^2 t}}\right)^{\sin^2 t}$ is equal to

Options
1. $\frac{n(n+1)}{2}$
2. n^2
3. n^2+n
4. n

Question Type : **MCQ**
Question ID : **7155051514**
Option 1 ID : **7155054553**
Option 2 ID : **7155054555**
Option 3 ID : **7155054554**
Option 4 ID : **7155054556**
Status : **Answered**
Chosen Option : **1**

Q.79 For three positive integers p, q, r, $x^{pq^2}=y^{qr}=z^{p^2r}$ and r = pq + 1 such that 3, 3 $\log_y x$, 3$\log_z$ y, 7$\log_x z$ are in A.P. with common difference $\frac{1}{2}$. Then r-p-q is equal to

Options
1. 2
2. -6
3. 6
4. 12

Question Type : **MCQ**
Question ID : **7155051512**
Option 1 ID : **7155054545**
Option 2 ID : **7155054547**
Option 3 ID : **7155054548**
Option 4 ID : **7155054546**
Status : **Not Answered**
Chosen Option : **--**

Q.80 Let p, q ∈ ℝ and $(1-\sqrt{3}i)^{200}=2^{199}(p+iq)$, $i=\sqrt{-1}$ Then p + q + q^2 and p – q + q^2 are roots of the equation.

Options
1. $x^2-4x-1=0$
2. $x^2+4x-1=0$
3. $x^2-4x+1=0$
4. $x^2+4x+1=0$

Question Type : **MCQ**
Question ID : **7155051503**
Option 1 ID : **7155054510**
Option 2 ID : **7155054511**
Option 3 ID : **7155054512**
Option 4 ID : **7155054509**
Status : **Not Answered**
Chosen Option : **--**

Section : **Mathematics Section B**

Q.81 The value of $\frac{8}{\pi}\int_0^{\frac{\pi}{2}} \frac{(\cos x)^{2023}}{(\sin x)^{2023}+(\cos x)^{2023}}\,dx$ is _____

Given Answer : --

Question Type : **SA**
Question ID : **7155051528**
Status : **Not Answered**

Q.82 Let a tangent to the curve $9x^2+16y^2 = 144$ intersect the coordinate axes at the points A and B. Then, the minimum length of the line segment AB is _____

Given Answer : --

Question Type : **SA**
Question ID : **7155051521**
Status : **Not Answered**

Q.83 The value of $12\int_0^3 \left|x^2-3x+2\right|dx$ is _____

Given Answer : --

Question Type : **SA**
Question ID : **7155051527**
Status : **Not Answered**

Q.84 A boy needs to select five courses from 12 available courses, out of which 5 courses are language courses. If he can choose at most two language courses, then the number of ways he can choose five courses is _____

Given Answer : **350**

Question Type : **SA**
Question ID : **7155051525**
Status : **Answered**

Q.85 The number of 9 digit numbers, that can be formed using all the digits of the number 123412341 so that the even digits occupy only even places, is _____

Given Answer : **2880**

Question Type : **SA**
Question ID : **7155051522**
Status : **Answered**

Q.86 Let $\lambda \in \mathbb{R}$ and let the equation E be $|x|^2-2|x|+|\lambda-3|=0$. Then the largest element in the set S = $\{x+\lambda : x \text{ is an integer solution of E}\}$ is _____

Given Answer : --

Question Type : **SA**
Question ID : **7155051526**
Status : **Not Answered**

Q.87 The 4th term of GP is 500 and its common ratio is $\frac{1}{m}$, $m \in \mathbb{N}$. Let S_n denote the sum of the first n terms of this GP. If $S_6 > S_5 + 1$ and $S_7 < S_6 + \frac{1}{2}$, then the number of possible values of m is

_____

Given Answer : --

Question Type : **SA**
Question ID : **7155051523**
Status : **Not Answered**

Q.88 Suppose $\sum_{r=0}^{2023} r^2\, {}^{2023}C_r = 2023 \times \alpha \times 2^{2022}$. Then the value of α is _____

Given Answer : --

Question Type : **SA**
Question ID : **7155051524**
Status : **Not Answered**

Q.89 Let C be the largest circle centred at (2,0) and inscribed in the ellipse $\frac{x^2}{36} + \frac{y^2}{16} = 1$.

If (1, α) lies on C, then $10\,\alpha^2$ is equal to _____

Given Answer : --

Question Type : **SA**
Question ID : **7155051529**
Status : **Not Answered**

Q.90 The shortest distance between the lines $\frac{x-2}{3} = \frac{y+1}{2} = \frac{z-6}{2}$ and $\frac{x-6}{3} = \frac{1-y}{2} = \frac{z+8}{0}$ is equal to

_____

Given Answer : --

Question Type : **SA**
Question ID : **7155051530**
Status : **Not Answered**

Competitive REASONING

Continued From Previous Issue ...

ALPHABET

(III) RELATIVE DISTANCE BETWEEN PAIRS OF LETTERS

In this type of questions you are required to ascertain the relative positions of letters of English alphabet and the relative distance between two letters in term of number of letters present in between the two letters in the keyword as well as in the English alphabet. Thus, you are required to find out such pairs of letters in the given word which do have as many letters between them in the word as in the alphabet.

Now consider the following examples :

1. How many such pairs of letters are there in the word CHRONICLE each of which has as many letters between them in the word as in the English alphabet ?

(1) None (2) One
(3) Two (4) Three
(5) More than three

[Indian Bank PO Exam, 2010]

Answer : (4)

3	8	18	15	14	9	3	12	5
C	H	R	O	N	I	C	L	E

2. How many such pairs of letters are there in the word PRATICLE each of which has as many letters between them in the word as in the English alphabet ?

(1) None (2) One
(3) Two (4) Three
(5) More than three

Answer : (3)

16	1	18	20	9	3	12	5
P	A	R	T	I	C	L	E

[Oriental Bank of Commerce Clerk Exam, 2010]

3. How many such pairs of letters are there in the word ENABLING, each of which has as many letters between them in the word as in the English alphabet ?

(1) None (2) One
(3) Two (4) Three
(5) More than three

[Haryana Gramin Bank Officer Exam, 2010]

Answer : (5)

5	14	1	2	12	9	14	7
E	N	A	B	L	I	N	G

4. How many such pairs of letters are there in the word OVERWHELM each of which has as many letters between them in the word as in the English alphabet ?

(1) None (2) One
(3) Two (4) Three
(5) More than three

[SBI Clerk Exam, 2010]

Answer : (5)

15	22	5	18	23	8	5	12	13
O	V	E	R	W	H	E	L	M

5. How many such pairs of letters are there in the word SHOULDER each of which has as many letters between them in the word as in the English alphabet ?

(1) None (2) One
(3) Two (4) Three
(5) More than three

[Gurgaon Gramin Bank Clerk Exam, 2010]

Answer : (3)

19	8	15	21	12	4	5	18
S	H	O	U	L	D	E	R

6. How many such pairs of letters are there in the word HOARDINGS each of which has as many letters between them in the word as in the English alphabet ?

(1) None (2) One
(3) Two (4) Three
(5) More than three

[Gurgaon Gramin Bank Officer Exam, 2010]

Answer : (4)

8	15	1	18	4	9	14	7	19
H	O	A	R	D	I	N	G	S

7. How many such pairs of letters are there in the word ORGANISED each of which has as many letters between them in the word as in the English alphabet ?

(1) None (2) One
(3) Two (4) Three
(5) More than three

[Punjab National Bank Clerk Exam, 2010]

Answer : (3)

15	18	7	1	14	9	19	5	4
O	R	G	A	N	I	S	E	D

8. How many such pairs of letters are there in the word DISCREDIT each of which has as many letters between them in the word as in the English alphabet ?

(1) None (2) One
(3) Two (4) Three
(5) More than three

[New India Assurance AO Exam, 2009]

www.QuestionPaper.org

Answer : (5)

4	9	19	3	18	5	4	9	20
D	I	S	C	R	E	D	I	T

9. How many such pairs of letters are there in the word CONFIRM each of which has as many letters between them in the word as in the English alphabet ?

(1) None (2) One
(3) Two (4) Three
(5) More than three

[PNB Specialist Officers' Exam, 2010]

Answer : (3)

3	15	14	6	9	18	13
C	O	N	F	I	R	M

10. How many such pairs of letters are there in the word SEDATIVE each of which has as many letters between them in the word as in the English alphabet ?

(1) None (2) One
(3) Two (4) Three
(5) More than three

[Management Aptitude Test, 2010]

Answer : (5)

19	5	4	1	20	9	22	5
S	E	D	A	T	I	V	E

11. How many such pairs of letters are there in the word CHARGES each of which has as many letters between them in the word as in the English alphabet ?

(1) None (2) One
(3) Two (4) Three
(5) More than three

[Common Management Admission Test, 2011]

Answer : (3)

3	8	1	18	7	5	19
C	H	A	R	G	E	S

12. How many such pairs of letters are there in the word STAPLER each of which has as many letters between them in the word as in the English alphabet ?

(1) None (2) One
(3) Two (4) Three
(5) More than three

[SBI Specialist Officer Exam, 2009]

Answer : (3)

19	20	1	16	12	5	18
S	T	A	P	L	E	R

13. How many such pairs of letters are in the word DOUBTS each of which has as many letters between them in the word as in the English alphabet ?

(1) None (2) One
(3) Two (4) Three
(5) None of these

[Indian Bank Clerk Exam, 2010]

Answer : (3)

4	15	21	2	20	19
D	O	U	B	T	S

14. How many pairs of letters are there in the words STRAIGHTFORWARD which have number of letters between them in the word equal to the number of letters between them in English alphabet ?

(1) Four (2) Five
(3) Six (4) Seven

[United India Insurance AO Exam, 2010]

Answer : (2)

19	20	18	1	9	7	8	20	6	15	18	23	1	18	4
S	T	R	A	I	G	H	T	F	O	R	W	A	R	D

15. How many such pairs of letters are there in the word ENGULFED each of which has as many letters between them in the word as in the English alphabet ?

(1) None (2) One
(3) Two (4) Three
(5) More than three

[Union Bank of India Clerk Exam, 2010]

Answer : (5)

5	14	7	21	12	6	5	4
E	N	G	U	L	F	E	D

16. How many such pairs of letters are there in the word PERFORATE each of which has as many letters between them in the word as in the English alphabet ?

(1) None (2) One
(3) Two (4) Three
(5) More than three

[Bank of India Banking Officer Exam, 2010]

Answers : (3)

16	5	18	6	15	18	1	20	5
P	E	R	F	O	R	A	T	E

17. How many such pairs of letters are there in the word CREDIBILITY each of which has only one letter between them in the word as also in the alphabet?

(1) None (2) One
(3) Two (4) Three
(5) More than three

[Bank P.O. Exam, 2008]

Answer : (3)

3	18	5	4	9	2	9	12	9	20	25
C	R	E	D	I	B	I	L	I	T	Y

Thus, there are two pairs of such letters.

www.Questionpaper.org

18. How many such pairs of letters are there in the word ATMOSPHERE which have as many letters between them in the word as in the English alphabet ?

(1) Two (2) Three
(3) Four (4) Five
(5) None of these

[Bank PO Exam, 2010]

Answer : (2)

1 20 13 15 19 16 8 5 18 5
A T M O S P H E R E

T [M O S] P H [E R] E
↓ ↓ ↓ ↓ ↓ ↓
T [S R Q] P H [G F] E

M [O S] P
↓ ↓ ↓
M [N O] P

Thus, there are three such pairs of letters.

19. How many such pairs of letters are there in the word 'NURSING' which have as many letters between them in the word as in the alphabet ?

(1) One (2) Three
(3) Five (4) Six
(5) None of these

[Bank P.O. Exam, 2010]

Answer: (2) 14 21 18 19 9 14 7
N U R S I N G

U [R] S ; [R S] ; I [N] G
↓ ↓ ↓ ↓ ↓ ↓
U [T] S I [H] G

Thus, there are three such pairs of letters.

20. How many pairs of letters are there in the word CREATION in which the difference between them is same as in the English alphabet ?

(1) One (2) Two
(3) Three (4) Four
(5) None of these

Answer : (2) 3 18 5 1 20 9 15 14
C R E A T I O N

Thus, there are two such pairs of letters : CE and ON

21. How many such pairs of letters are there in the word 'SUBSTANCE' each of which has as many letters between them in the word (in both forward and backward directions) as in the English alphabet ?

(1) None (2) One (3) Two
(4) Three (5) More than three

[IBPS Specialist Officer CWE, 11.03.2012]

22. How many such pairs of letters are there in the word STREAMING each of which has as many letters between them in the word as in the English alphabet ? (in both forward and backward directions)

(1) None (2) One (3) Two
(4) Three (5) More than three

[IBPS Bank Clerk CWE, 27.11.2011]

23. How many such pairs of letters are there in the word 'DAREDEVIL' each of which has as many letters between them in the word as in the English alphabet ? (in both forward and backward directions)

(1) None (2) One (3) Two
(4) Three (5) More than three

[IBPS Bank Clerk CWE, 27.11.2011]

24. How many such pairs of letters are there in the word PRODUCTION each of which has as many letters between them (in both forward and backward directions) in the word, as they have between them in the English alphabetical series?

(1) None (2) One (3) Two
(4) Three (5) Four

[Central Bank of India Clerk Exam, 2011]

25. How many such pairs of letters are there in the word INTRUDE each of which has as many letters between them in the word (in both forward and backward directions) as they have between them in the English alphabetical order?

(1) None (2) One (3) Two
(4) Three (5) Four

[Oriental Bank of Commerce Clerk Exam, 2011]

EXPLANATIONS

21. (4) 19 21 2 19 20 1 14 3 5
S U B S T A N C E

22. (4) 19 20 18 5 1 13 9 14 7
S T R E A M I N G

23. (5) 4 1 18 5 4 5 22 9 12
D A R E D E V I L

24. (4) 16 18 15 4 21 3 20 9 15 14
P R O D U C T I O N

25. (3) 9 14 20 18 21 4 5
I N T R U D E

(To be Continued ....)

www.questionpaper.org