




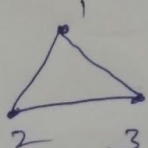

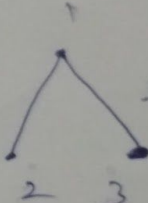
Activity 7 (Module 1):

Activity-7:-
Non-Isomorphic graphs

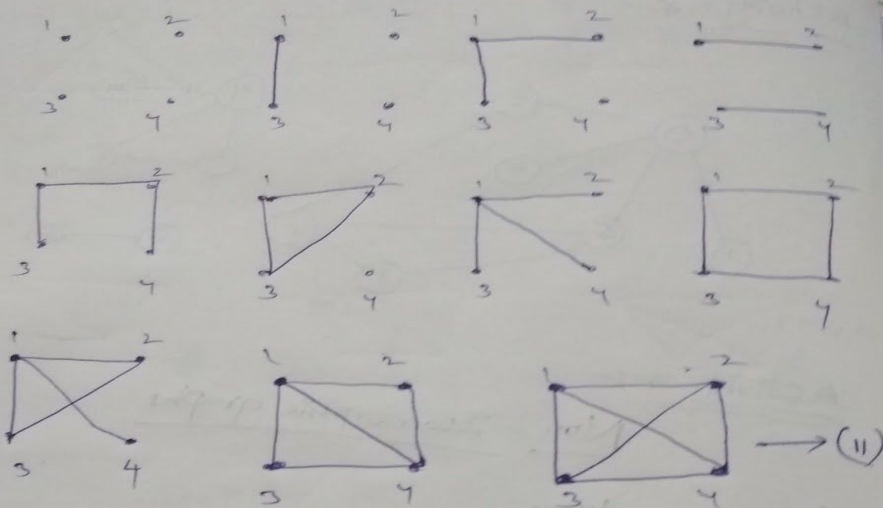
1) 2-vertices

  $\rightarrow 2$

2) 3-vertices

    $\rightarrow 4$

3) 4-vertices



4) \rightarrow 5 vertices

