MathEasily.com Name: .....

Identify fractions on a number line

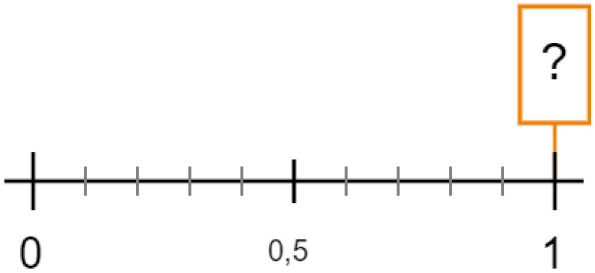

$\frac{9}{10}$ 1 $\frac{2}{5}$ $\frac{2}{4}$ $\frac{2}{10}$

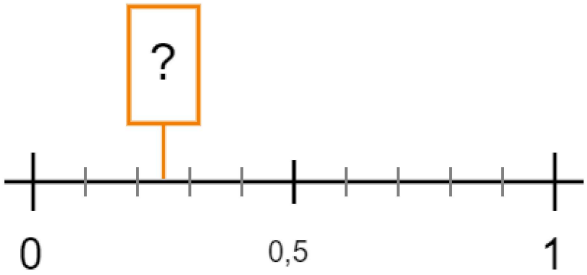

$\frac{2}{4}$ $\frac{3}{5}$ $\frac{5}{5}$ $\frac{3}{10}$ $\frac{1}{4}$

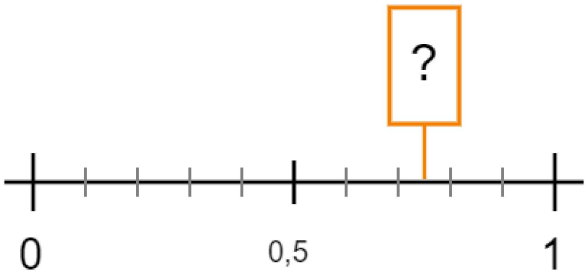

$\frac{2}{6}$ $\frac{6}{8}$ $\frac{3}{3}$ $\frac{1}{4}$ $\frac{3}{7}$

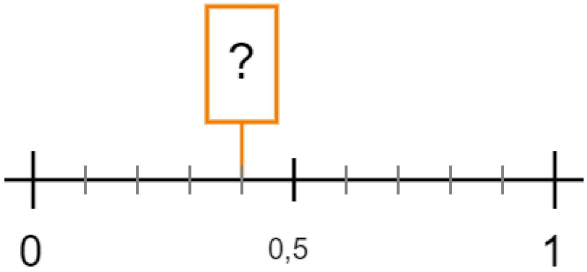

1 $\frac{7}{9}$ $\frac{4}{5}$ $\frac{1}{2}$ $\frac{2}{5}$

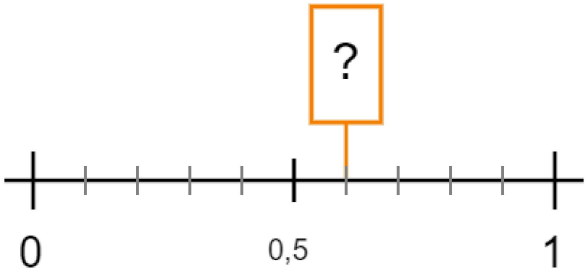

$\frac{7}{9}$ $\frac{6}{10}$ 1 $\frac{2}{6}$ $\frac{4}{8}$

Download worksheets and play online here:

https://matheasily.com/fractions-number-line.html

MathEasily.com

Answers

Identify fractions on a number line

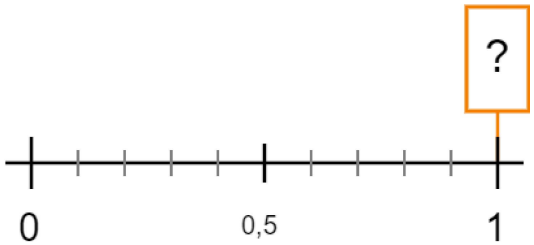

1

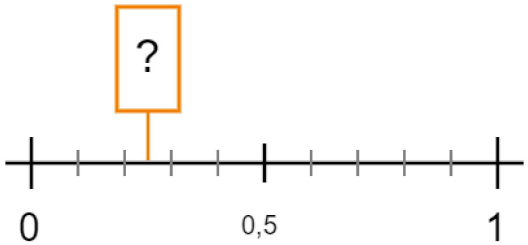

$\frac{1}{4}$

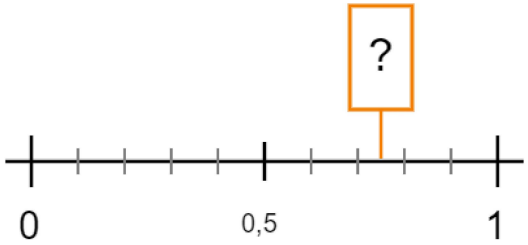

$\frac{6}{8}$

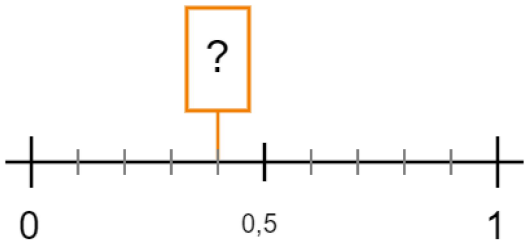

$\frac{2}{5}$

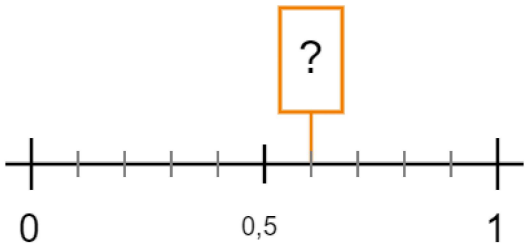

$\frac{6}{10}$