ATIVIDADE

1.Pinte o quadradinho que indica quantas figuras tem ao lado.

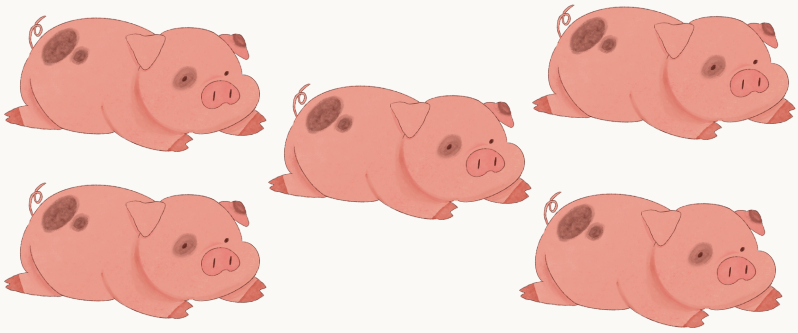

10	3
7	5

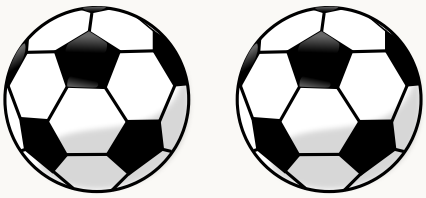

4	0
1	2

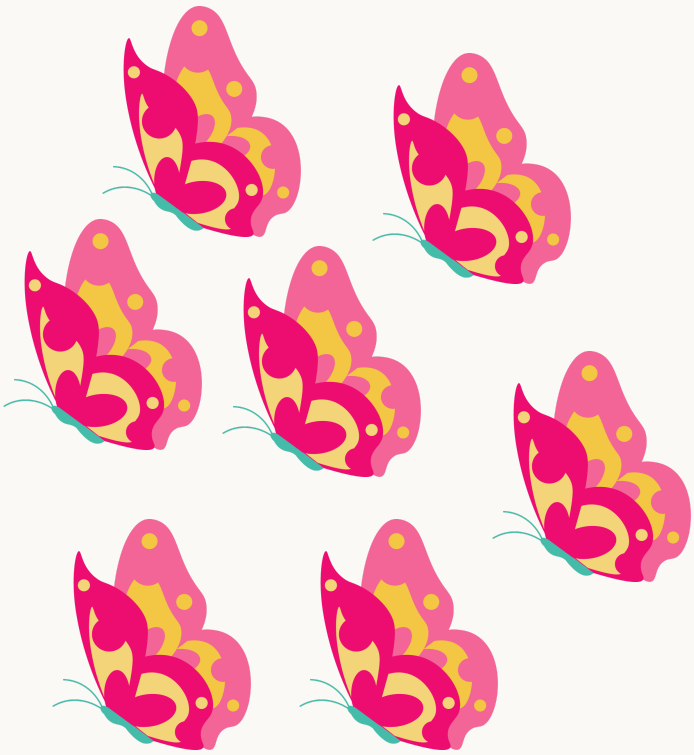

11	9
7	8

2.

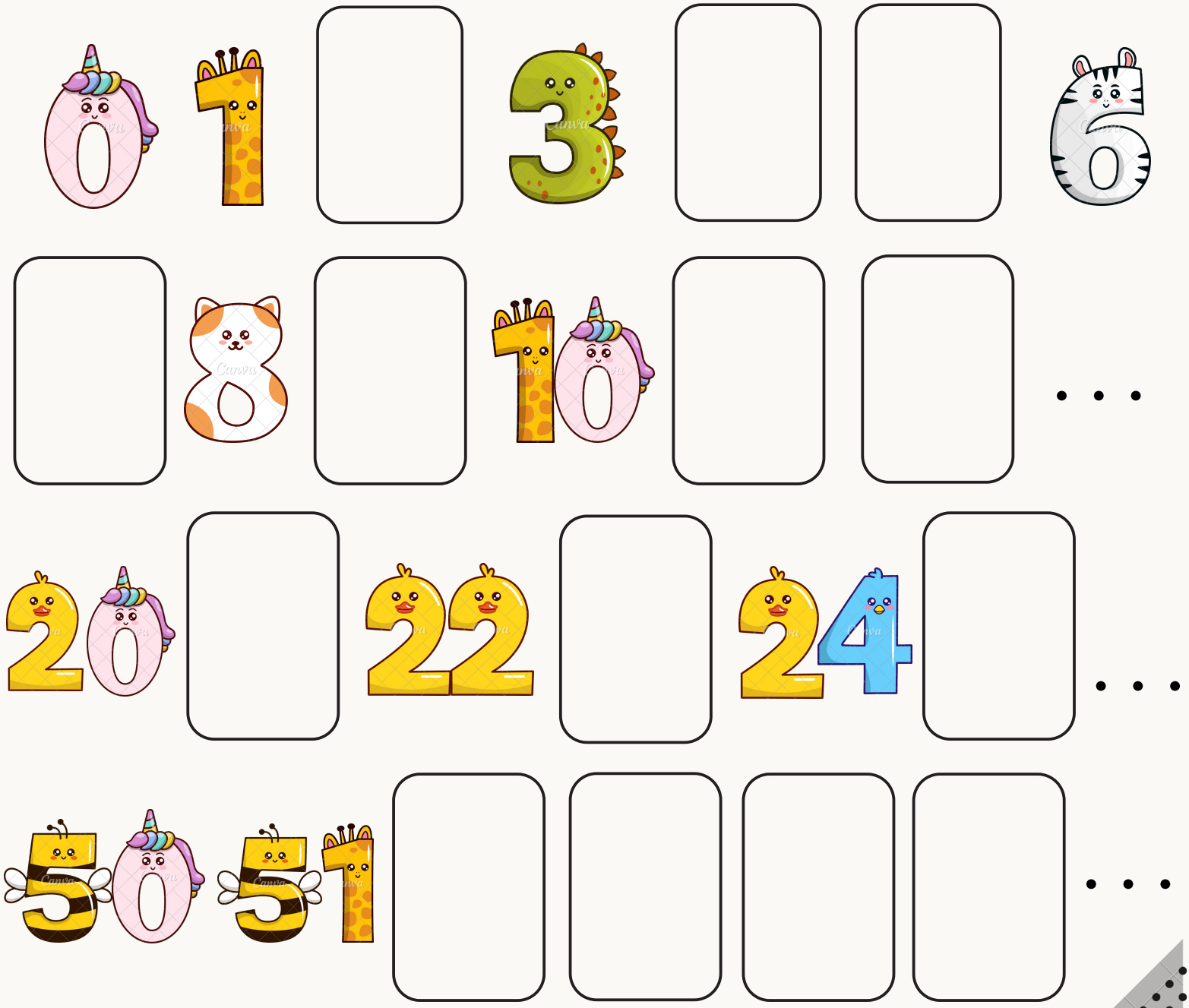

Escreva no espaço em branco, o número que falta na fila.

3. Desenhe o objeto que falta e escreva a quantidade de objetos que deveria estar nas caixas abaixo.

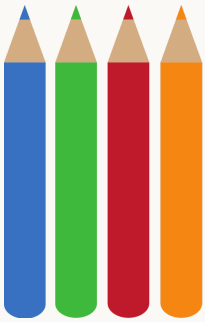

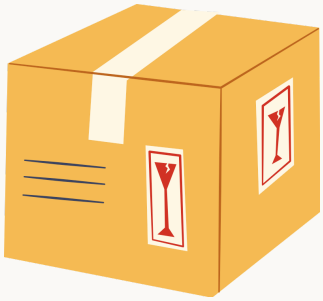

5

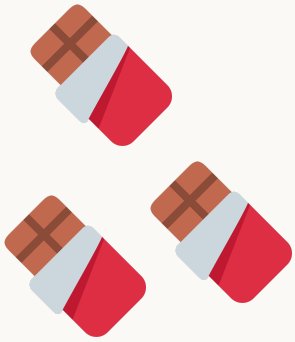

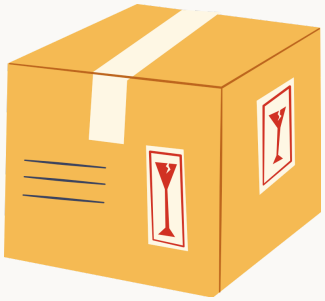

4

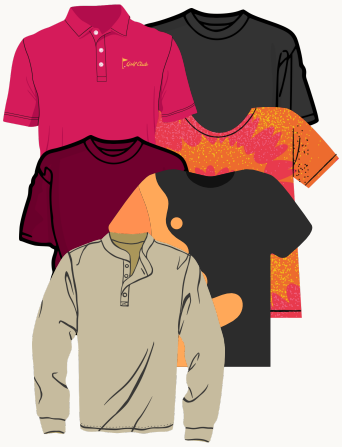

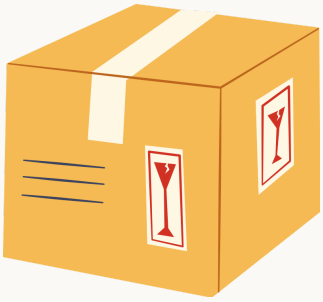

7

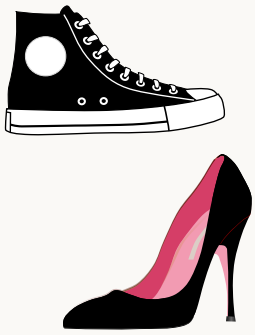

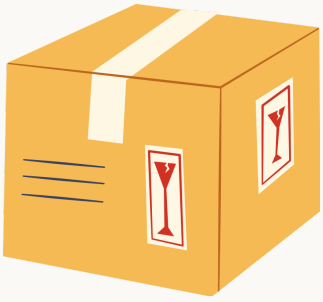

3