NAMA : **Haidar Guhardy M**

NIM : **19051397005**

PRODI : **D4 MI A 19**

Latihan

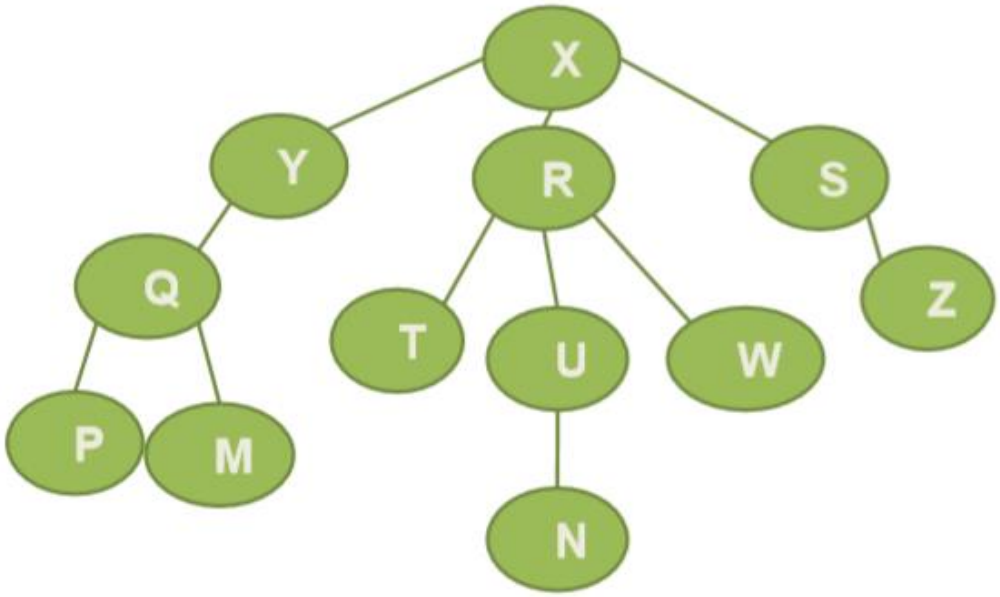

- **Ancestor (N)** = **U, R, X**
- **Descendant (Y)** = **Q, P, M**
- **Parent (Z)** = **S**
- **Child (Q)** = **P, M**
- **Sibling (U)** = **T, W**
- **Size** = **12**
- **Height** = **4**
- **Root** = **X**
- **Leaf** = **P, M, T, N, W, Z**
- **Degree (R)** = **4**

Diagram Venn

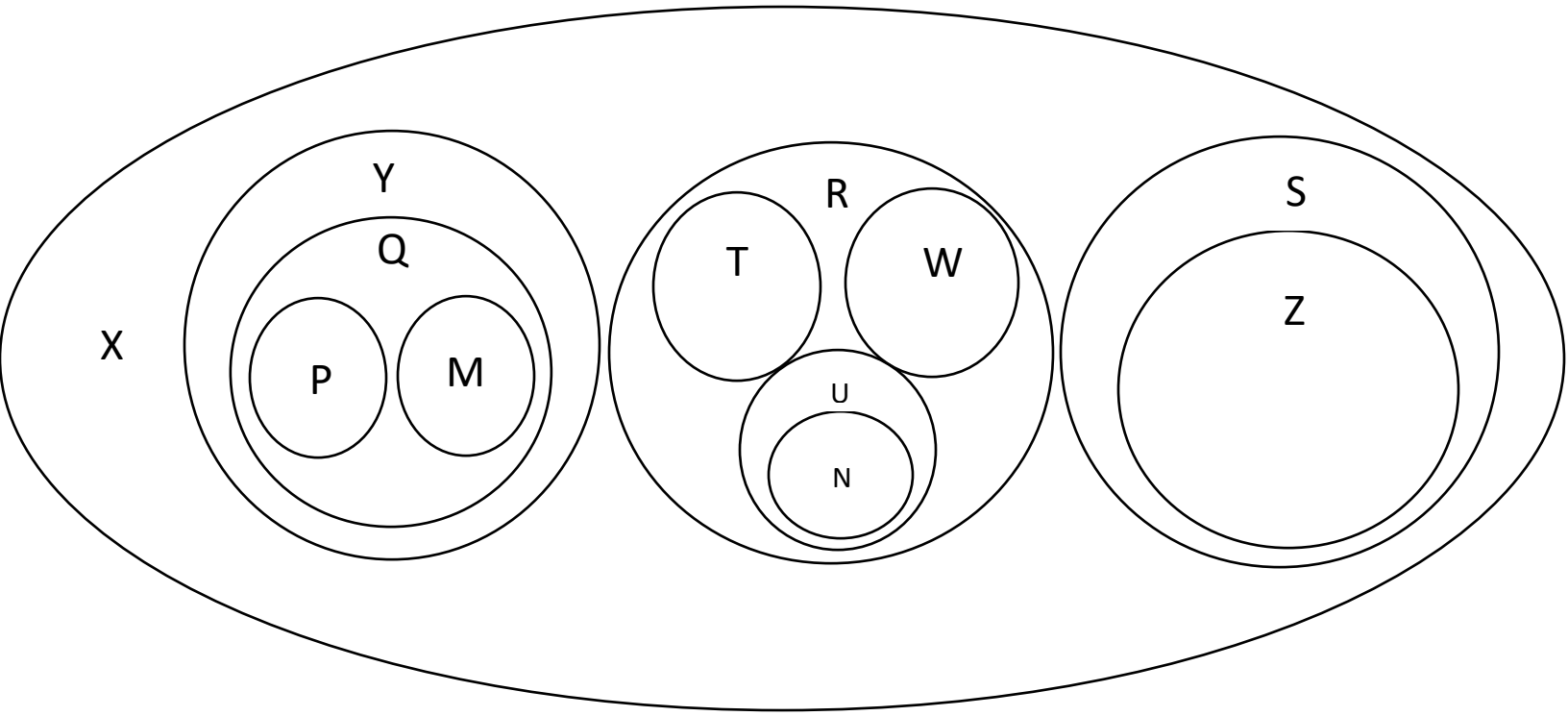

Notasi Kurung

(X(Y(Q(P,M)), R(T,U(N),W), S(Z)))

Notasi Tingkat

X			
	Y		
		Q	
			P
			M
	R		
		T	
		U	
			N
		W	
	S		
		Z	

Latihan

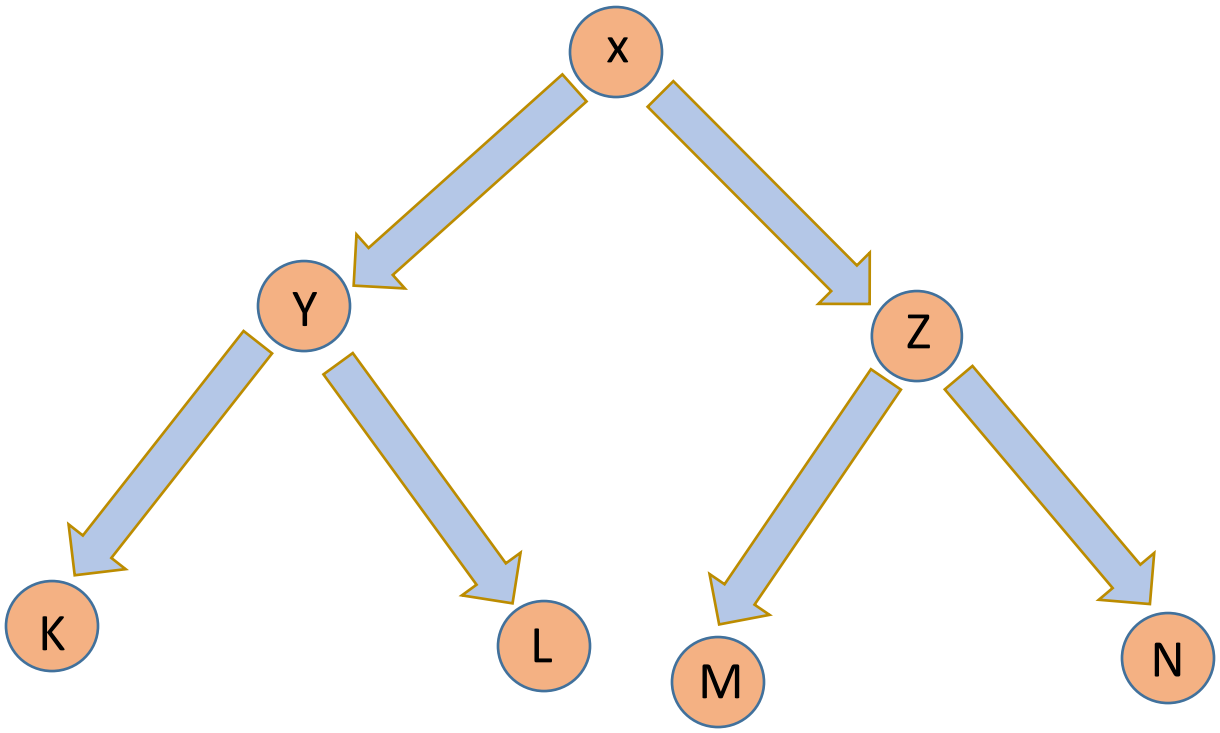

- Gambarkan pohon biner dengan ketentuan sbb :
  - Ancestor (M) = Z, X
  - Descendant (Y) = K, L
  - Parent (N) = Z
  - Child (Z) = M, N
  - Sibling (Y) = Z
  - Size = 7
  - Height = 3
  - Root = X
  - Leaf = K, L, M, N

Pohon Biner

Latihan

- Telusuri pohon biner berikut dengan menggunakan metode pre, in, post !

Latihan 1

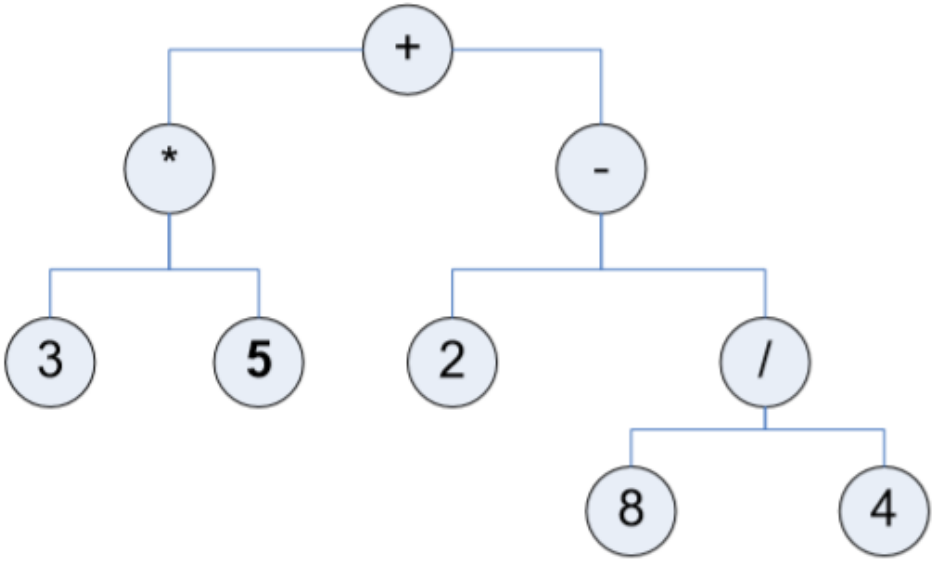

Latihan 2

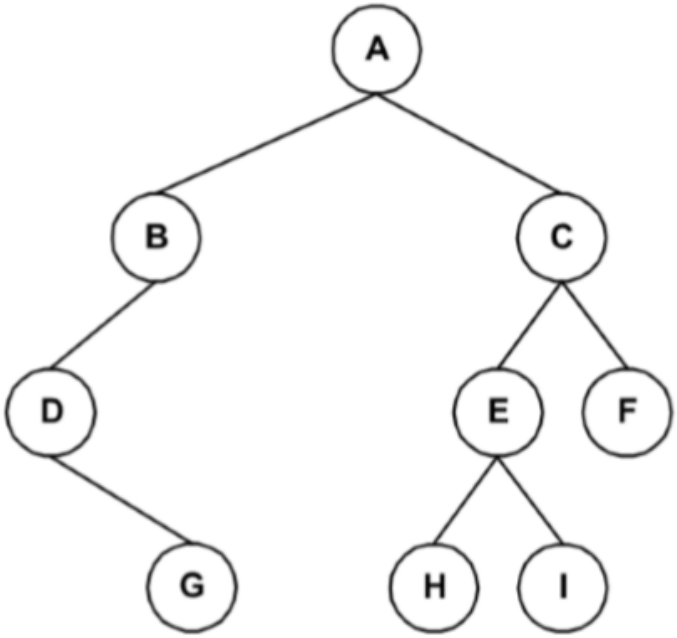

Latihan 1

- **Preorder Traversal = + * 3 5 – 2 / 8 4**
- **Inorder Traversal = 3 * 5 + 2 – 8 / 4**
- **Postorder Traversal = 3 5 * 8 4 / 2 - +**

Latihan 2

- **Preorder Traversal = A B D G C E H I F**
- **Inorder Traversal = G D B A H I E C F**
- **Postorder Traversal = G D B H I E F C A**