ई महाभूमि

सत्यमेव जयते
महाराष्ट्र शासन
GOVERMENT OF MAHARASHTRA
मुख्य कार्यालय : महसूल व वन विभाग, मंत्रालय, मुंबई-32
राज्य समन्वयक कार्यालय :
2 व 3 मजला नवीन प्रशासकीय इमारत, जमाबंदी आयुक्त आणि संचालक,
भूमि अभिलेख कार्यालय, महाराष्ट्र राज्य, पुणे.

Participant ID	1311668100089
Participant Name	POOJA DAULAT PATOLE
Test Center Name	RR INFO
Test Date	31/08/2023
Test Time	9:00 AM - 11:00 AM
Subject	Talathi
Registration Photo	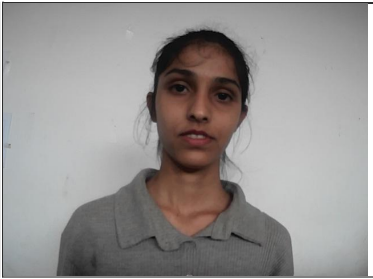
Capture Photo	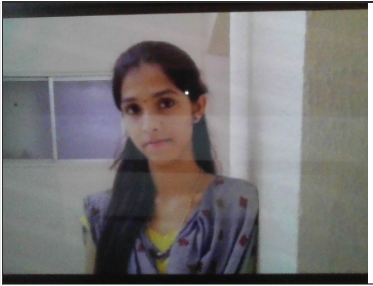
Upload Photo	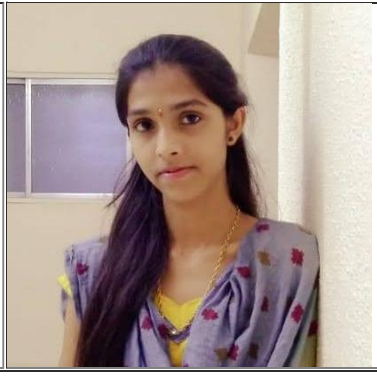

Section : **Marathi Language**

Q.1 'ग्रंथ उजळती अज्ञानाच्या, अंधाराच्या राती' या काव्यपंक्तीतील 'अज्ञान' या शब्दाचा विरुद्धार्थी शब्द ओळखा.

Ans

✗ 1. तिमिर

✗ 2. अडाणी

✗ 3. अंधार

✓ 4. ज्ञान

Question Type : **MCQ**
Question ID : **630680334990**
Option 1 ID : **6306801303215**
Option 2 ID : **6306801303216**
Option 3 ID : **6306801303213**
Option 4 ID : **6306801303214**
Status : **Answered**
Chosen Option : **4**
Marks : **2**

Q.2 खालील वाक्यातील प्रयोग ओळखा.

तिची फुले माळून झाली.

Ans

✗ 1. नवीन कर्मणी

✓ 2. समापन कर्मणी प्रयोग

✗ 3. कर्मणी प्रयोग

✗ 4. पुराण कर्मणी

Question Type : **MCQ**
Question ID : **630680334987**
Option 1 ID : **6306801303201**
Option 2 ID : **6306801303204**
Option 3 ID : **6306801303203**
Option 4 ID : **6306801303202**
Status : **Answered**
Chosen Option : **2**
Marks : **2**

Q.3 'माशा मारणे' या शब्दार्थाचा वाक्यात उपयोग झालेले खालीलपैकी योग्य विधान ओळखा.

Ans
✗ 1. पावसाळ्यात माशा माराव्या लागतील.
✗ 2. माशा मारू नये.
✓ 3. बेरोजगार युवक माशा मारत आहेत.
✗ 4. माशा मारल्या तर पाप लागेल.

Question Type : **MCQ**
Question ID : **630680334998**
Option 1 ID : **6306801303247**
Option 2 ID : **6306801303246**
Option 3 ID : **6306801303245**
Option 4 ID : **6306801303248**
Status : **Answered**
Chosen Option : **3**
Marks : **2**

Q.4 खालील शब्दाचा योग्य अर्थ ओळखा.

व्यासपीठ

Ans
✗ 1. लेखन करण्याची जागा
✗ 2. जेवण करण्याची जागा
✓ 3. भाषण करण्याची जागा
✗ 4. वाचन करण्याची जागा

Question Type : **MCQ**
Question ID : **630680335001**
Option 1 ID : **6306801303258**
Option 2 ID : **6306801303260**
Option 3 ID : **6306801303257**
Option 4 ID : **6306801303259**
Status : **Answered**
Chosen Option : **3**
Marks : **2**

Q.5 'प्रकाशवाटा' हे आत्मचरित्र कोणी लिहिले?

Ans
✔ 1. प्रकाश आमटे
✘ 2. अशोक कामटे
✘ 3. बाबा आमटे
✘ 4. शिवाजी सावंत

Question Type : **MCQ**
Question ID : **630680335003**
Option 1 ID : **6306801303266**
Option 2 ID : **6306801303268**
Option 3 ID : **6306801303265**
Option 4 ID : **6306801303267**
Status : **Answered**
Chosen Option : **3**
Marks : **0**

Q.6 खालील वाक्याचा प्रकार ओळखा.

'दिव्यत्वाची जेथे प्रचिती, तेथे कर माझे जुळती'.

Ans
✘ 1. संयुक्त वाक्य
✔ 2. मिश्र वाक्य
✘ 3. केवल वाक्य
✘ 4. संकेतार्थी वाक्य

Question Type : **MCQ**
Question ID : **630680334983**
Option 1 ID : **6306801303187**
Option 2 ID : **6306801303186**
Option 3 ID : **6306801303185**
Option 4 ID : **6306801303188**
Status : **Answered**
Chosen Option : **1**
Marks : **0**

Q.7 'तिमिरातून तेजाकडे' या पुस्तकाचे लेखक कोण आहेत?

Ans

✗ 1. विजय तेंडुलकर

✗ 2. अनिल अवचट

✓ 3. डॉ. नरेंद्र दाभोळकर

✗ 4. वि. वा. शिरवाडकर

Question Type : **MCQ**
Question ID : **630680335004**
Option 1 ID : **6306801303271**
Option 2 ID : **6306801303272**
Option 3 ID : **6306801303269**
Option 4 ID : **6306801303270**
Status : **Answered**
Chosen Option : **3**
Marks : **2**

Q.8 'ग्रंथ शिकविती माणुसकी, अन् ग्रंथ शिकविती शांती' या काव्यपंक्तीतील 'शांती' या शब्दाचा विरुद्धार्थी शब्द ओळखा.

Ans

✗ 1. कुशांती

✓ 2. अशांती

✗ 3. भक्ती

✗ 4. बेशांती

Question Type : **MCQ**
Question ID : **630680334991**
Option 1 ID : **6306801303219**
Option 2 ID : **6306801303217**
Option 3 ID : **6306801303220**
Option 4 ID : **6306801303218**
Status : **Answered**
Chosen Option : **2**
Marks : **2**

Q.9 'ग्रंथ आमुचे साथी, ग्रंथ आमुच्या हाती' या काव्यपंक्तीतील 'साथी' या शब्दाचा समानार्थी शब्द ओळखा.

Ans

✗ 1. पुस्तके

✗ 2. सात

✓ 3. सोबती

✗ 4. रोग

Question Type : **MCQ**
Question ID : **630680334988**
Option 1 ID : **6306801303207**
Option 2 ID : **6306801303208**
Option 3 ID : **6306801303206**
Option 4 ID : **6306801303205**
Status : **Answered**
Chosen Option : **3**
Marks : **2**

Q.10 खालील म्हणीचा योग्य अर्थ ओळखा.

'झाकली मूठ सव्वा लाखाची'

Ans

✗ 1. भांडणाचा दोष एकाच पक्षाकडे राहत नाही.

✗ 2. पैशाने सर्व कामे साध्य होतात.

✓ 3. आपले गुणावगुण झाकून ठेवावेत, तोंडाने त्यांचा उच्चार करू नये.

✗ 4. सर्वत्र परिस्थिती एकसारखी असते.

Question Type : **MCQ**
Question ID : **630680334995**
Option 1 ID : **6306801303236**
Option 2 ID : **6306801303235**
Option 3 ID : **6306801303233**
Option 4 ID : **6306801303234**
Status : **Answered**
Chosen Option : **3**
Marks : **2**

Q.11 खालील शब्दाचा समास ओळखा.

राजपुत्र

Ans

✗ 1. बहुव्रीही समास

✓ 2. तत्पुरुष समास

✗ 3. अव्ययीभाव समास

✗ 4. द्विगु समास

Question Type : **MCQ**
Question ID : **630680334993**
Option 1 ID : **6306801303227**
Option 2 ID : **6306801303226**
Option 3 ID : **6306801303225**
Option 4 ID : **6306801303228**
Status : **Answered**
Chosen Option : **2**
Marks : **2**

Q.12 खालील वाक्प्रचाराचा योग्य अर्थ ओळखा.

'गाशा गुंडाळणे'.

Ans

✗ 1. माया करणे.

✗ 2. प्रहार करणे.

✓ 3. निघून जाणे.

✗ 4. मन कठोर करणे.

Question Type : **MCQ**
Question ID : **630680334997**
Option 1 ID : **6306801303243**
Option 2 ID : **6306801303242**
Option 3 ID : **6306801303241**
Option 4 ID : **6306801303244**
Status : **Answered**
Chosen Option : **2**
Marks : **0**

Q.13 खालील शब्दाचा योग्य अर्थ ओळखा.

रामबाण

Ans
✗ 1. संगम
✗ 2. शीतपेय
✗ 3. नांदी
✓ 4. अचूक गुणकारी

Question Type : **MCQ**
Question ID : **630680335002**
Option 1 ID : **6306801303263**
Option 2 ID : **6306801303261**
Option 3 ID : **6306801303264**
Option 4 ID : **6306801303262**
Status : **Answered**
Chosen Option : **4**
Marks : **2**

Q.14 खालील वाक्याचे नकारार्थी वाक्यात रूपांतर केलेले योग्य विधान ओळखा.

मोहनला तेथे थांबवा.

Ans
✗ 1. मोहनला पुढे थांबवा.
✓ 2. मोहनला पुढे जाऊ देऊ नका.
✗ 3. मोहनला थांबवा.
✗ 4. मोहनला पुढे जाऊ द्या.

Question Type : **MCQ**
Question ID : **630680334981**
Option 1 ID : **6306801303180**
Option 2 ID : **6306801303179**
Option 3 ID : **6306801303178**
Option 4 ID : **6306801303177**
Status : **Answered**
Chosen Option : **2**
Marks : **2**

Q.15 'वाचन आहे प्रवास सुंदर, नव्या नव्या ज्ञानाचा' या काव्यपंक्तीतील 'सुंदर' या शब्दाचा विरुद्धार्थी शब्द ओळखा.

Ans

✗ 1. मोहक

✓ 2. कुरूप

✗ 3. ललना

✗ 4. रूपवान

Question Type : **MCQ**
Question ID : **630680334992**
Option 1 ID : **6306801303224**
Option 2 ID : **6306801303223**
Option 3 ID : **6306801303221**
Option 4 ID : **6306801303222**
Status : **Answered**
Chosen Option : **2**
Marks : **2**

Q.16 'सळो की पळो करणे' या शब्दार्थाचा वाक्यात उपयोग झालेले खालीलपैकी योग्य विधान ओळखा.

Ans

✗ 1. माझा पहिला नंबर आला आणि मला सळो की पळो झाले.

✗ 2. राहूलला नोकरी लागली आणि त्याला सळो की पळो झाले.

✓ 3. उंदरांनी पिकांची नासधूस करून शेतकऱ्याला सळो की पळो करून सोडले.

✗ 4. वैभवला लॉटरी लागली आणि त्याला सळो की पळो झाले.

Question Type : **MCQ**
Question ID : **630680335000**
Option 1 ID : **6306801303254**
Option 2 ID : **6306801303255**
Option 3 ID : **6306801303253**
Option 4 ID : **6306801303256**
Status : **Answered**
Chosen Option : **3**
Marks : **2**

Q.17 'या ग्रंथांच्या तेजामधूनी जन्मा येते क्रांती' या काव्यपंक्तीतील 'क्रांती' या शब्दाचा समानार्थी शब्द ओळखा.

Ans

✗ 1. शांती

✓ 2. परिवर्तन

✗ 3. शक्ती

✗ 4. भक्ती

Question Type : **MCQ**
Question ID : **630680334989**
Option 1 ID : **6306801303211**
Option 2 ID : **6306801303212**
Option 3 ID : **6306801303209**
Option 4 ID : **6306801303210**
Status : **Answered**
Chosen Option : **2**
Marks : **2**

Q.18 खालील वाक्यार्थ लक्षात घेऊन 'पीतांबर' या शब्दाचा समास ओळखा.

समुद्र कन्या लक्ष्मी पीतांबराची सहचारिणी आहे.

Ans

✗ 1. द्विगु समास

✓ 2. बहुव्रीही समास

✗ 3. अव्ययीभाव समास

✗ 4. तत्पुरुष समास

Question Type : **MCQ**
Question ID : **630680334994**
Option 1 ID : **6306801303229**
Option 2 ID : **6306801303231**
Option 3 ID : **6306801303232**
Option 4 ID : **6306801303230**
Status : **Answered**
Chosen Option : **4**
Marks : **0**

Q.19 खालील शब्दाचा अर्थ ओळखा.

चव

Ans
✗ 1. गोड
✗ 2. तिखट
✗ 3. आंबट
✓ 4. रुची

Question Type : **MCQ**
Question ID : **630680334985**
Option 1 ID : **6306801303195**
Option 2 ID : **6306801303193**
Option 3 ID : **6306801303194**
Option 4 ID : **6306801303196**
Status : **Answered**
Chosen Option : **4**
Marks : **2**

Q.20 खालील शब्दाच्या योग्य अर्थाचे विधान ओळखा.

स्पर्धा

Ans
✗ 1. ससा आणि कासवात वैर झाले होते.
✗ 2. ससा आणि कासवाची मैत्री झाली होती.
✓ 3. ससा आणि कासवाची शर्यत लागली होती.
✗ 4. ससा आणि कासवाचे भांडण लागले होते.

Question Type : **MCQ**
Question ID : **630680334984**
Option 1 ID : **6306801303192**
Option 2 ID : **6306801303190**
Option 3 ID : **6306801303191**
Option 4 ID : **6306801303189**
Status : **Answered**
Chosen Option : **3**
Marks : **2**

Q.21 खालील प्रश्नार्थी वाक्याचे आज्ञार्थी वाक्यात रूपांतर केलेले योग्य विधान ओळखा.

मुलांनो, चांगला अभ्यास कराल का?

Ans

✗ 1. मुले चांगला अभ्यास करतात.

✗ 2. मुलांनो चांगला अभ्यास केला तर पास व्हाल.

✓ 3. मुलांनो, चांगला अभ्यास करा.

✗ 4. मुले किती चांगला अभ्यास करतात.

Question Type : **MCQ**
Question ID : **630680334982**
Option 1 ID : **6306801303182**
Option 2 ID : **6306801303184**
Option 3 ID : **6306801303181**
Option 4 ID : **6306801303183**
Status : **Answered**
Chosen Option : **2**
Marks : **0**

Q.22 खालील वाक्यातील प्रयोग ओळखा.

मुलाने मांजरास मारले.

Ans

✗ 1. पुराण कर्मणी

✗ 2. समापन कर्मणी प्रयोग

✗ 3. कर्मणी प्रयोग

✓ 4. भावे प्रयोग

Question Type : **MCQ**
Question ID : **630680334986**
Option 1 ID : **6306801303200**
Option 2 ID : **6306801303198**
Option 3 ID : **6306801303197**
Option 4 ID : **6306801303199**
Status : **Answered**
Chosen Option : **3**
Marks : **0**

Q.23 'एका मुंगीचे महाभारत' हे पुस्तक कोणी लिहिले?

Ans

✔ 1. गंगाधर गाडगीळ

✘ 2. वि. स. खांडेकर

✘ 3. विलास पाटील

✘ 4. रंगनाथ पठारे

Question Type : **MCQ**
Question ID : **630680335005**
Option 1 ID : **6306801303275**
Option 2 ID : **6306801303273**
Option 3 ID : **6306801303274**
Option 4 ID : **6306801303276**
Status : **Answered**
Chosen Option : **1**
Marks : **2**

Q.24 'तोंडावर येणे' या शब्दार्थाचा वाक्यात उपयोग झालेले खालीलपैकी योग्य विधान ओळखा.

Ans

✘ 1. तोंडावर पडल्यावर खूप लागले.

✔ 2. परीक्षा तोंडावर आली आहे.

✘ 3. तोंडावर रूमाल टाक.

✘ 4. तोंडावर पुरळ आले आहे.

Question Type : **MCQ**
Question ID : **630680334999**
Option 1 ID : **6306801303251**
Option 2 ID : **6306801303252**
Option 3 ID : **6306801303249**
Option 4 ID : **6306801303250**
Status : **Answered**
Chosen Option : **2**
Marks : **2**

Q.25 खालील म्हणीचा योग्य अर्थ ओळखा.

'बुडत्याचा पाय खोलात'.

Ans
✗ 1. मोठ्या माणसाच्या ठिकाणी दोष हे असतात.
✗ 2. जो वेळेला हजर असतो त्याचा फायदा होतो.
✗ 3. पैशाने सर्व कामे साध्य होतात.
✓ 4. अवनती होऊ लागली म्हणजे अनेक बाजूंनी होऊ लागते.

Question Type : **MCQ**
Question ID : **630680334996**
Option 1 ID : **6306801303237**
Option 2 ID : **6306801303240**
Option 3 ID : **6306801303239**
Option 4 ID : **6306801303238**
Status : **Answered**
Chosen Option : **4**
Marks : **2**

Section : **English Language**

Q.1 Select the most appropriate meaning of the given proverb.
Empty bags can't stand upright.

Ans
✓ 1. A poor or hungry person cannot discharge their duties well.
✗ 2. Sacks must be filled with sand to use it as barriers.
✗ 3. A friend cannot help others if he is in trouble.
✗ 4. To gain financial benefits, one must cut down expenses.

Question Type : **MCQ**
Question ID : **630680334961**
Option 1 ID : **6306801303097**
Option 2 ID : **6306801303099**
Option 3 ID : **6306801303098**
Option 4 ID : **6306801303100**
Status : **Answered**
Chosen Option : **3**
Marks : **0**

Q.2 Select the most appropriate option to fill in the blank.

My college starts _____ 10 a.m.

Ans
- ✗ 1. in
- ✓ 2. at
- ✗ 3. for
- ✗ 4. on

Question Type : **MCQ**
Question ID : **630680334930**
Option 1 ID : **6306801302975**
Option 2 ID : **6306801302973**
Option 3 ID : **6306801302976**
Option 4 ID : **6306801302974**
Status : **Answered**
Chosen Option : **2**
Marks : **2**

Q.3 Select the most appropriate option to fill in the blank.

I have _____ work to do than I did yesterday.

Ans
- ✗ 1. most
- ✗ 2. many
- ✓ 3. more
- ✗ 4. much

Question Type : **MCQ**
Question ID : **630680334942**
Option 1 ID : **6306801303024**
Option 2 ID : **6306801303022**
Option 3 ID : **6306801303021**
Option 4 ID : **6306801303023**
Status : **Answered**
Chosen Option : **3**
Marks : **2**

Q.4 Identify the spelling errors in the following sentence and select the correctly spelt sentence from the given options.

The apex coart made the observetion while sentenceing a man to five years of imprisonment for torturring his wife and abeting her suicide.

Ans

✗ 1. The apex court made the obsarvation while sentencing a man to five years of imprisonment for torturring his wife and abeting her suicide

✓ 2. The apex court made the observation while sentencing a man to five years of imprisonment for torturing his wife and abetting her suicide

✗ 3. The apex court made the observasion while sentencing a man to five years of imprisonment for torturring his wife and abetting her suicide

✗ 4. The apex court made the obsarvetion while sentenceing a man to five years of imprisonment for torturing his wife and abetting her suiecide

Question Type : **MCQ**
Question ID : **630680334906**
Option 1 ID : **6306801302880**
Option 2 ID : **6306801302877**
Option 3 ID : **6306801302879**
Option 4 ID : **6306801302878**
Status : **Answered**
Chosen Option : **2**
Marks : **2**

Q.5 Parts of the following sentence have been given as options. Select the option that contains an error.

I usually love to read in night.

Ans

✓ 1. In

✗ 2. To

✗ 3. Love

✗ 4. Usually

Question Type : **MCQ**
Question ID : **630680334938**
Option 1 ID : **6306801303007**
Option 2 ID : **6306801303006**
Option 3 ID : **6306801303008**
Option 4 ID : **6306801303005**
Status : **Answered**
Chosen Option : **1**
Marks : **2**

Q.6 Select the most appropriate article to fill in the blank. Select 'No article' if no article is required.

I met _____ old man down the lane yesterday.

Ans 1. a

2. an

3. No article

4. the

Note: For this question, discrepancy is found in question/answer. Full Marks is being awarded to all candidates.

Question Type : **MCQ**
Question ID : **630680334944**
Option 1 ID : **6306801303029**
Option 2 ID : **6306801303030**
Option 3 ID : **6306801303032**
Option 4 ID : **6306801303031**
Status : **Answered**
Chosen Option : **2**
Marks : **2**

Q.7 Select the most appropriate meaning of the given proverb.
A bad workman blames his tools.

Ans 1. It is said when someone has blamed a mistake or failure on the things that they use to work.

2. It is said when someone has blamed a mistake or failure on his co-workers.

3. It is said when someone has blamed a mistake or failure on the circumstances.

4. It is said when someone has blamed himself for a mistake or failure.

Note: For this question, discrepancy is found in question/answer. Full Marks is being awarded to all candidates.

Question Type : **MCQ**
Question ID : **630680334966**
Option 1 ID : **6306801303118**
Option 2 ID : **6306801303119**
Option 3 ID : **6306801303120**
Option 4 ID : **6306801303117**
Status : **Answered**
Chosen Option : **3**
Marks : **2**

Q.8 **Select the most appropriate option to fill in the blank and make a grammatically correct sentence.**
This journal is very popular and is _____ twice a month.

Ans
✔ 1. published
✘ 2. appears
✘ 3. appeared
✘ 4. appearing

Question Type : **MCQ**
Question ID : **630680334965**
Option 1 ID : **6306801303116**
Option 2 ID : **6306801303113**
Option 3 ID : **6306801303114**
Option 4 ID : **6306801303115**
Status : **Answered**
Chosen Option : **2**
Marks : **0**

Q.9 **Select the most appropriate ANTONYM of the given word.**
Artificial

Ans
✔ 1. Natural
✘ 2. Unreal
✘ 3. Bogus
✘ 4. FALSE

Question Type : **MCQ**
Question ID : **630680334967**
Option 1 ID : **6306801303124**
Option 2 ID : **6306801303123**
Option 3 ID : **6306801303121**
Option 4 ID : **6306801303122**
Status : **Answered**
Chosen Option : **1**
Marks : **2**

Q.10 **Select the most appropriate question tag to fill in the blank.**

It is not our place and I feel we shouldn't say anything, _____

Ans
✔ 1. should we?
✘ 2. could we?
✘ 3. would we?
✘ 4. do we?

Question Type : **MCQ**
Question ID : **630680334934**
Option 1 ID : **6306801302990**
Option 2 ID : **6306801302991**
Option 3 ID : **6306801302992**
Option 4 ID : **6306801302989**
Status : **Answered**
Chosen Option : **1**
Marks : **2**

Q.11 Select the most appropriate articles to fill in the blanks (ø indicates no article needed).

Burj Khalifa is _____ tallest building in _____ whole world.

Ans
✔ 1. the; the
✘ 2. ø; the
✘ 3. the; ø
✘ 4. ø; ø

Question Type : **MCQ**
Question ID : **630680334931**
Option 1 ID : **6306801302979**
Option 2 ID : **6306801302977**
Option 3 ID : **6306801302978**
Option 4 ID : **6306801302980**
Status : **Answered**
Chosen Option : **1**
Marks : **2**

Q.12 Select the most appropriate meaning of the underlined idiom in the following sentence.

His idea of starting a cafe where only robots will serve food is just <u>a flash in the pan</u>.

Ans
✔ 1. A momentary success
✘ 2. A narrow escape
✘ 3. An evil intention
✘ 4. A huge attraction

Question Type : **MCQ**
Question ID : **630680334907**
Option 1 ID : **6306801302881**
Option 2 ID : **6306801302883**
Option 3 ID : **6306801302882**
Option 4 ID : **6306801302884**
Status : **Answered**
Chosen Option : **4**
Marks : **0**

Q.13 Select the correctly spelt word to fill in the blank.

_____ is to be learnt by all.

Ans
✘ 1. Etiquett
✔ 2. Etiquette
✘ 3. Etiquete
✘ 4. Etiqquette

Question Type : **MCQ**
Question ID : **630680334932**
Option 1 ID : **6306801302981**
Option 2 ID : **6306801302984**
Option 3 ID : **6306801302983**
Option 4 ID : **6306801302982**
Status : **Answered**
Chosen Option : **2**
Marks : **2**

Q.14 Select the option that expresses the given sentence in passive voice.
The child will pick up the cute puppy.

Ans
✔ 1. The cute puppy will be picked up by the child.
✘ 2. The cute puppy will have been picked up by the child.
✘ 3. The cute puppy would be picked up by the child.
✘ 4. The cute puppy will pick up the child.

Question Type : **MCQ**
Question ID : **630680334968**
Option 1 ID : **6306801303128**
Option 2 ID : **6306801303126**
Option 3 ID : **6306801303127**
Option 4 ID : **6306801303125**
Status : **Answered**
Chosen Option : **3**
Marks : **0**

Q.15 Select the option that can substitute the underlined segment in the given sentence to make it grammatically and contextually correct.
You <u>shall had</u> a holiday tomorrow.

Ans
✔ 1. shall have
✘ 2. had
✘ 3. shall has
✘ 4. has shall

Question Type : **MCQ**
Question ID : **630680334964**
Option 1 ID : **6306801303111**
Option 2 ID : **6306801303109**
Option 3 ID : **6306801303110**
Option 4 ID : **6306801303112**
Status : **Answered**
Chosen Option : **2**
Marks : **0**

Q.16 Select the most appropriate punctuation mark to fill in the blank.

I loved reading Hitesh's book, The Future of Mankind _____ The Anthropocene and the Climate Crisis.

Ans
✘ 1. ; (semicolon)
✔ 2. : (colon)
✘ 3. ' (apostrophe)
✘ 4. , (comma)

Question Type : **MCQ**
Question ID : **630680334937**
Option 1 ID : **6306801303002**
Option 2 ID : **6306801303003**
Option 3 ID : **6306801303004**
Option 4 ID : **6306801303001**
Status : **Answered**
Chosen Option : **2**
Marks : **2**

Q.17 Select the most appropriate synonym of the given word.

Solitary

Ans
✔ 1. Isolated
✘ 2. Strict
✘ 3. Flexible
✘ 4. Hasty

Question Type : **MCQ**
Question ID : **630680334908**
Option 1 ID : **6306801302887**
Option 2 ID : **6306801302885**
Option 3 ID : **6306801302888**
Option 4 ID : **6306801302886**
Status : **Answered**
Chosen Option : **1**
Marks : **2**

Q.18 Select the most appropriate option to fill in the blank.
Farha _____ some blueberry muffins for breakfast now.

Ans
✘ 1. will be make
✔ 2. is making
✘ 3. had made
✘ 4. was making

Question Type : **MCQ**
Question ID : **630680334969**
Option 1 ID : **6306801303131**
Option 2 ID : **6306801303130**
Option 3 ID : **6306801303132**
Option 4 ID : **6306801303129**
Status : **Answered**
Chosen Option : **3**
Marks : **0**

Q.19 The following sentence has been split into four segments. Identify the segment that contains a grammatical error.

A ceiling fan is one that is mount / on the ceiling of your room, runs on electricity / and uses rotating blades which cut the air / to produce airflow.

Ans
✔ 1. A ceiling fan is one that is mount
✘ 2. to produce airflow
✘ 3. on the ceiling of your room, runs on electricity
✘ 4. and uses rotating blades which cuts the air

Question Type : **MCQ**
Question ID : **630680334933**
Option 1 ID : **6306801302985**
Option 2 ID : **6306801302988**
Option 3 ID : **6306801302986**
Option 4 ID : **6306801302987**
Status : **Answered**
Chosen Option : **3**
Marks : **0**

Q.20 Select the most appropriate adverb to fill in the blank.

My mother's food preparations are always _____ delicious.

Ans
- ✗ 1. ordinarily
- ✗ 2. shockingly
- ✗ 3. suddenly
- ✓ 4. surprisingly

Question Type : **MCQ**
Question ID : **630680334940**
Option 1 ID : **6306801303016**
Option 2 ID : **6306801303015**
Option 3 ID : **6306801303014**
Option 4 ID : **6306801303013**
Status : **Answered**
Chosen Option : **2**
Marks : **0**

Q.21 Select the option that expresses the given sentence in passive voice.

Hassan was flying a kite.

Ans
- ✓ 1. A kite was being flown by Hassan.
- ✗ 2. A kite was flown by Hassan.
- ✗ 3. A kite being flown by Hassan.
- ✗ 4. A kite will be flown by Hassan.

Question Type : **MCQ**
Question ID : **630680334936**
Option 1 ID : **6306801302998**
Option 2 ID : **6306801302997**
Option 3 ID : **6306801302999**
Option 4 ID : **6306801303000**
Status : **Answered**
Chosen Option : **3**
Marks : **0**

Q.22 Identify the most appropriate ANTONYM of the given word.

Clever

Ans
- ✗ 1. Impractical
- ✗ 2. Canned
- ✗ 3. Unoriginal
- ✓ 4. Dull

Question Type : **MCQ**
Question ID : **630680334939**
Option 1 ID : **6306801303011**
Option 2 ID : **6306801303009**
Option 3 ID : **6306801303010**
Option 4 ID : **6306801303012**
Status : **Answered**
Chosen Option : **4**
Marks : **2**

Q.23 Part of the given sentence that has been underlined contains an error. Select the option that correctly rectifies the error.

<u>It is been raining</u> cats and dogs since 8 a.m.

Ans
- ✗ 1. It has rained
- ✗ 2. It will rain
- ✓ 3. It has been raining
- ✗ 4. It is raining

Question Type : **MCQ**
Question ID : **630680334935**
Option 1 ID : **6306801302995**
Option 2 ID : **6306801302996**
Option 3 ID : **6306801302994**
Option 4 ID : **6306801302993**
Status : **Answered**
Chosen Option : **3**
Marks : **2**

Q.24 Select the most appropriate punctuation to fill in the blank.

I bought books written by Ruskin Bond _____ Jane Austen and Agatha Christie yesterday.

Ans
- ✓ 1. , (comma)
- ✗ 2. “ (double quotation mark)
- ✗ 3. - (hyphen)
- ✗ 4. ‘ (single quotation mark)

Question Type : **MCQ**
Question ID : **630680334943**
Option 1 ID : **6306801303025**
Option 2 ID : **6306801303027**
Option 3 ID : **6306801303028**
Option 4 ID : **6306801303026**
Status : **Answered**
Chosen Option : **1**
Marks : **2**

Q.25 Select the most appropriate question tag to fill in the blank.

You're coming to the party, _____?

Ans
1. won't you
2. aren't you ✔
3. can't you
4. don't you

Question Type : **MCQ**
Question ID : **630680334941**
Option 1 ID : **6306801303019**
Option 2 ID : **6306801303017**
Option 3 ID : **6306801303020**
Option 4 ID : **6306801303018**
Status : **Answered**
Chosen Option : **2**
Marks : **2**

Section : **General Knowledge**

Q.1 1870 मध्ये जन्मलेले _____, हे स्वातंत्र्यपूर्व भारतातील इतिहासकार होते आणि त्यांनी कलकत्ता विद्यापीठाचे कुलगुरू म्हणूनही काम केले होते.

Ans
1. सत्येंद्रनाथ बोस
2. यदुनाथ सरकार ✔
3. श्रीनिवास रामानुजन
4. सी.व्ही. रमण

Question Type : **MCQ**
Question ID : **630680334963**
Option 1 ID : **6306801303107**
Option 2 ID : **6306801303108**
Option 3 ID : **6306801303105**
Option 4 ID : **6306801303106**
Status : **Answered**
Chosen Option : **4**
Marks : **0**

Q.2 खालीलपैकी कोणती माहिती भारताच्या माहिती अधिकार अधिनियमांतर्गतच्या प्रकटीकरणातून (disclosure) वगळलेली नाही?

Ans
1. परदेशी शासनाकडून विश्वासात घेतलेली माहिती
2. रस्ते करार आणि पायाभूत सुविधांच्या तपशिलाशी संबंधित माहिती ✔
3. मंत्रिमंडळ दस्तावेज
4. मंत्रीपरिषदेचा विचारविमर्श

Question Type : **MCQ**
Question ID : **630680334971**
Option 1 ID : **6306801303139**
Option 2 ID : **6306801303140**
Option 3 ID : **6306801303137**
Option 4 ID : **6306801303138**
Status : **Answered**
Chosen Option : **2**
Marks : **2**

Q.3 अग्र विभाजी ऊती काय म्हणून वैशिष्ट्यीकृत आहेत?

Ans
- ✗ 1. द्वितीयक विभाजी ऊती
- ✗ 2. पार्श्व विभाजी ऊती
- ✗ 3. अपस्थानिक विभाजी ऊती
- ✓ 4. प्राथमिक विभाजी ऊती

Question Type : **MCQ**
Question ID : **630680334919**
Option 1 ID : **6306801302930**
Option 2 ID : **6306801302929**
Option 3 ID : **6306801302931**
Option 4 ID : **6306801302932**
Status : **Answered**
Chosen Option : **4**
Marks : **2**

Q.4 What does the term 'plastochron' refer to?

Ans
- ✗ 1. A type of plastid involved in pigment synthesis
- ✗ 2. A measure of chlorophyll content in leaves
- ✓ 3. Time gap between two successive primordia
- ✗ 4. A unit of photosynthetic capacity

Question Type : **MCQ**
Question ID : **630680334920**
Option 1 ID : **6306801302935**
Option 2 ID : **6306801302933**
Option 3 ID : **6306801302934**
Option 4 ID : **6306801302936**
Status : **Answered**
Chosen Option : **2**
Marks : **0**

Q.5 भारतातील खालीलपैकी कोणत्या गव्हर्नर-जनरल अंतर्गतच्या न्यायप्रणाली म्हणून फौजदारी अदालत आणि दिवाणी अदालत यांची सर्वप्रथम स्थापना करण्यात आली?

Ans
- ✗ 1. लॉर्ड हेस्टिंग
- ✗ 2. लॉर्ड कॉर्नवॉलिस
- ✗ 3. लॉर्ड वेलस्ली
- ✓ 4. वॉरन हेस्टिंग्ज

Question Type : **MCQ**
Question ID : **630680334916**
Option 1 ID : **6306801302920**
Option 2 ID : **6306801302917**
Option 3 ID : **6306801302918**
Option 4 ID : **6306801302919**
Status : **Answered**
Chosen Option : **1**
Marks : **0**

Q.6 जुलै 2022 मध्ये, उत्तराखंडने पोलीस ॲपसह आपली पहिल्याच प्रकारची कोणती सेवा सुरू केली?

Ans
- ✗ 1. उच्च न्यायालयाच्या कामकाजाचे ऑनलाईन स्ट्रीमिंग
- ✗ 2. जिल्हा न्यायालयाच्या कामकाजाचे ऑनलाईन स्ट्रीमिंग
- ✓ 3. ई-एफआयआर (e-FIR)
- ✗ 4. महिला ठाणे

Question Type : **MCQ**
Question ID : **630680334953**
Option 1 ID : **6306801303065**
Option 2 ID : **6306801303068**
Option 3 ID : **6306801303066**
Option 4 ID : **6306801303067**
Status : **Answered**
Chosen Option : **3**
Marks : **2**

Q.7 **माहितीचा अधिकार (RTI) अधिनियमातील सुधारणांनुसार, _____ हे केंद्रीय आणि राज्य माहिती आयुक्तांचा कार्यकाळ आणि वेतन ठरवते.**

Ans
- ✗ 1. भारतीय संसद
- ✗ 2. भारताचे सर्वोच्च न्यायालय
- ✗ 3. भारताचे राष्ट्रपती
- ✓ 4. केंद्र सरकार

Question Type : **MCQ**
Question ID : **630680334970**
Option 1 ID : **6306801303134**
Option 2 ID : **6306801303133**
Option 3 ID : **6306801303135**
Option 4 ID : **6306801303136**
Status : **Answered**
Chosen Option : **2**
Marks : **0**

Q.8 **नागरिकत्व दुरुस्ती कायदा 2005 नुसार, कोणत्या दोन देशांचे नागरिक हे भारताचे परदेशी नागरिक म्हणून नोंदणी करण्यातून वगळले गेले होते?**

Ans
- ✓ 1. पाकिस्तान आणि बांगलादेश
- ✗ 2. नेपाळ आणि भूतान
- ✗ 3. मालदीव आणि श्रीलंका
- ✗ 4. चीन आणि कोरिया

Question Type : **MCQ**
Question ID : **630680334952**
Option 1 ID : **6306801303062**
Option 2 ID : **6306801303064**
Option 3 ID : **6306801303063**
Option 4 ID : **6306801303061**
Status : **Answered**
Chosen Option : **2**
Marks : **0**

Q.9 19 मे 2023 रोजी, प्रकाशित झालेल्या 'गट्स ॲमिडस्ट ब्लडबाथ' (Guts Amidst Bloodbath) या पुस्तकात खालीलपैकी कोणत्या क्रिकेटपटूची कथा आहे?

Ans
- ✗ 1. रवी शास्त्री
- ✗ 2. सुनील गावस्कर
- ✗ 3. कपिल देव
- ✓ 4. अंशुमन गायकवाड

Question Type : **MCQ**
Question ID : **630680334915**
Option 1 ID : **6306801302916**
Option 2 ID : **6306801302915**
Option 3 ID : **6306801302914**
Option 4 ID : **6306801302913**
Status : **Answered**
Chosen Option : **3**
Marks : **0**

Q.10 खालीलपैकी कोणता प्राणी शेतकऱ्याचा मित्र म्हणून ओळखला जातो?

Ans
- ✗ 1. उंदीर
- ✗ 2. पोपट
- ✗ 3. सुतार मुंगी
- ✓ 4. गांडूळ

Question Type : **MCQ**
Question ID : **630680334918**
Option 1 ID : **6306801302928**
Option 2 ID : **6306801302927**
Option 3 ID : **6306801302926**
Option 4 ID : **6306801302925**
Status : **Answered**
Chosen Option : **4**
Marks : **2**

Q.11 _____ मध्ये लढलेल्या लढाईनंतर मीर जाफर बंगालचा नवाब बनला.

Ans
- ✓ 1. प्लासी
- ✗ 2. चौसा
- ✗ 3. बक्सर
- ✗ 4. तालिकोटा

Question Type : **MCQ**
Question ID : **630680334962**
Option 1 ID : **6306801303101**
Option 2 ID : **6306801303104**
Option 3 ID : **6306801303102**
Option 4 ID : **6306801303103**
Status : **Answered**
Chosen Option : **1**
Marks : **2**

Q.12 In February 2023, the Government launched a mobile app named Khanan Prahari. This app is designed to report unauthorised mining of which of the following elements?

Ans
- ✗ 1. Bauxite
- ✓ 2. Coal
- ✗ 3. Lithium
- ✗ 4. Gold

Question Type : **MCQ**
Question ID : **630680334949**
Option 1 ID : **6306801303049**
Option 2 ID : **6306801303050**
Option 3 ID : **6306801303051**
Option 4 ID : **6306801303052**
Status : **Answered**
Chosen Option : **4**
Marks : **0**

Q.13 In May 2023, CBI filed a corruption case against which international company's top executives?

Ans
- ✗ 1. Google
- ✗ 2. Coca Cola
- ✓ 3. Rolls Royce
- ✗ 4. Amazon

Question Type : **MCQ**
Question ID : **630680334950**
Option 1 ID : **6306801303053**
Option 2 ID : **6306801303056**
Option 3 ID : **6306801303055**
Option 4 ID : **6306801303054**
Status : **Answered**
Chosen Option : **4**
Marks : **0**

Q.14 भारतात, खालीलपैकी कोणते मंत्रालय नागरिकत्वाशी संबंधित आहे?

Ans
- ✗ 1. विधी व न्याय मंत्रालय
- ✗ 2. अल्पसंख्याक व्यवहार मंत्रालय
- ✗ 3. संरक्षण मंत्रालय
- ✓ 4. गृह मंत्रालय

Question Type : **MCQ**
Question ID : **630680334917**
Option 1 ID : **6306801302921**
Option 2 ID : **6306801302924**
Option 3 ID : **6306801302922**
Option 4 ID : **6306801302923**
Status : **Answered**
Chosen Option : **1**
Marks : **0**

Q.15 खालीलपैकी कोण महाराष्ट्रातील शेतकरी संघटना व शेतकरी महिला आघाडीचे संस्थापक होते?

Ans
- ✗ 1. जयश्री भोसले
- ✗ 2. विवेक वेलणकर
- ✓ 3. शरद अनंतराव जोशी
- ✗ 4. रुही तिवारी

Question Type : **MCQ**
Question ID : **630680334946**
Option 1 ID : **6306801303039**
Option 2 ID : **6306801303040**
Option 3 ID : **6306801303037**
Option 4 ID : **6306801303038**
Status : **Answered**
Chosen Option : **3**
Marks : **2**

Q.16 लडाख कोणत्या प्रकारच्या पारिस्थितिक व्यवस्थेसाठी ओळखला जातो?

Ans
- ✓ 1. शीत वाळवंट
- ✗ 2. उष्णकटिबंधीय
- ✗ 3. भरती-ओहोटीचा
- ✗ 4. वर्षावने

Question Type : **MCQ**
Question ID : **630680334922**
Option 1 ID : **6306801302942**
Option 2 ID : **6306801302943**
Option 3 ID : **6306801302944**
Option 4 ID : **6306801302941**
Status : **Answered**
Chosen Option : **1**
Marks : **2**

Q.17 G20 भारताची तिसरी पर्यावरण आणि हवामान शाश्वतता कार्य गट (ECSWG) ची बैठक मे 2023 मध्ये _____ येथे संपन्न झाली.

Ans
- ✓ 1. मुंबई
- ✗ 2. कोलकाता
- ✗ 3. चेन्नई
- ✗ 4. दिल्ली

Question Type : **MCQ**
Question ID : **630680334913**
Option 1 ID : **6306801302905**
Option 2 ID : **6306801302908**
Option 3 ID : **6306801302906**
Option 4 ID : **6306801302907**
Status : **Answered**
Chosen Option : **1**
Marks : **2**

Q.18 जेव्हा तुम्ही MS-पॉवरपॉईंट प्रेझेंटेशनमध्ये एक नवीन स्लाईड इन्सर्ट करता. तेव्हा नवीन स्लाईडची डिझाईन/बॅकग्राउंड _____ असेल.

Ans
- ✗ 1. पूर्णतः पांढरी बॅकग्राउंड – ठरवू शकत नाही
- ✓ 2. प्रेझेंटेशनमधील इतर स्लाईड्सप्रमाणे
- ✗ 3. निळ्या रंगाची रिक्त स्लाईड
- ✗ 4. रिक्त डिझाईन

Question Type : **MCQ**
Question ID : **630680334980**
Option 1 ID : **6306801303176**
Option 2 ID : **6306801303175**
Option 3 ID : **6306801303174**
Option 4 ID : **6306801303173**
Status : **Answered**
Chosen Option : **2**
Marks : **2**

Q.19 'Swachh Toycathon', a unique competition to make toys from 'waste', was launched by which of the following ministries?

Ans
- ✗ 1. Ministry of Agriculture & Farmers Welfare
- ✗ 2. Ministry of Commerce and Industry
- ✓ 3. Ministry of Housing and Urban Affaires
- ✗ 4. Ministry of Animal Husbandry, Dairying And Fisheries

Question Type : **MCQ**
Question ID : **630680334914**
Option 1 ID : **6306801302909**
Option 2 ID : **6306801302911**
Option 3 ID : **6306801302912**
Option 4 ID : **6306801302910**
Status : **Answered**
Chosen Option : **1**
Marks : **0**

Q.20 हिंदुस्थान रिपब्लिकन असोसिएशन (HRA) ची स्थापना _____ वर्षी झाली होती.

Ans
- ✓ 1. 1923
- ✗ 2. 1924
- ✗ 3. 1922
- ✗ 4. 1921

Question Type : **MCQ**
Question ID : **630680334947**
Option 1 ID : **6306801303043**
Option 2 ID : **6306801303044**
Option 3 ID : **6306801303042**
Option 4 ID : **6306801303041**
Status : **Answered**
Chosen Option : **4**
Marks : **0**

Q.21 महाराष्ट्रातील खालील समाजसुधारकांपैकी कोण हे नर्मदा बचाव आंदोलनाशी संबंधित होते?

Ans
- ✗ 1. गोपाळ अग्रवाल
- ✗ 2. ए.आर. शिंदे
- ✗ 3. विठ्ठल शास्त्री
- ✓ 4. बाबा आमटे

Question Type : **MCQ**
Question ID : **630680334945**
Option 1 ID : **6306801303034**
Option 2 ID : **6306801303036**
Option 3 ID : **6306801303035**
Option 4 ID : **6306801303033**
Status : **Answered**
Chosen Option : **2**
Marks : **0**

Q.22 जोग धबधब्यासाठी कोणती नदी ओळखली जाते?

Ans
- ✗ 1. तुंगभद्रा नदी
- ✗ 2. महानदी
- ✗ 3. कृष्णा नदी
- ✓ 4. शरावती नदी

Question Type : **MCQ**
Question ID : **630680334921**
Option 1 ID : **6306801302937**
Option 2 ID : **6306801302940**
Option 3 ID : **6306801302939**
Option 4 ID : **6306801302938**
Status : **Answered**
Chosen Option : **4**
Marks : **2**

Q.23 2011 च्या जनगणनेनुसार, भारतातील कोणत्या राज्यात लोकसंख्येची घनता सर्वात कमी आहे?

Ans
- ✓ 1. अरुणाचल प्रदेश
- ✗ 2. मिझोराम
- ✗ 3. नागालँड
- ✗ 4. सिक्कीम

Question Type : **MCQ**
Question ID : **630680334912**
Option 1 ID : **6306801302901**
Option 2 ID : **6306801302903**
Option 3 ID : **6306801302904**
Option 4 ID : **6306801302902**
Status : **Answered**
Chosen Option : **1**
Marks : **2**

Q.24 बालकांच्या मोफत आणि अनिवार्य (RTE) शिक्षणाचा अधिनियम, 2009 _____ रोजी अंमलात आणला गेला.

Ans
- ✗ 1. 2 ऑक्टोबर 2009
- ✓ 2. 1 एप्रिल 2010
- ✗ 3. 15 ऑगस्ट 2009
- ✗ 4. 1 एप्रिल 2009

Question Type : **MCQ**
Question ID : **630680334951**
Option 1 ID : **6306801303059**
Option 2 ID : **6306801303060**
Option 3 ID : **6306801303058**
Option 4 ID : **6306801303057**
Status : **Answered**
Chosen Option : **3**
Marks : **0**

Q.25 मे 2023 मध्ये, खालीलपैकी कोणत्या राज्यात मिग-21 जेटचा अपघात झाला?

Ans
- ✓ 1. राजस्थान
- ✗ 2. पंजाब
- ✗ 3. हरियाणा
- ✗ 4. मध्यप्रदेश

Question Type : **MCQ**
Question ID : **630680334948**
Option 1 ID : **6306801303047**
Option 2 ID : **6306801303046**
Option 3 ID : **6306801303045**
Option 4 ID : **6306801303048**
Status : **Answered**
Chosen Option : **4**
Marks : **0**

Section : **General Intelligence**

Q.1 At what rate percentage per annum on simple interest will a sum of money double itself in 16 years?

Ans
- ✗ 1. 5.6%
- ✗ 2. 12.5%
- ✓ 3. 6.25%
- ✗ 4. 2.5%

Question Type : **MCQ**
Question ID : **630680334974**
Option 1 ID : **6306801303151**
Option 2 ID : **6306801303150**
Option 3 ID : **6306801303149**
Option 4 ID : **6306801303152**
Status : **Answered**
Chosen Option : **4**
Marks : **0**

Q.2 दिलेली मालिका तर्कदृष्ट्या पूर्ण होण्यासाठी प्रश्नचिन्हाच्या (?) जागी खालीलपैकी कोणता पर्याय आला पाहिजे?
3, 5, 9, 17, 33, ?

Ans
✗ 1. 66
✓ 2. 65
✗ 3. 61
✗ 4. 63

Question Type : **MCQ**
Question ID : **630680334910**
Option 1 ID : **6306801302893**
Option 2 ID : **6306801302894**
Option 3 ID : **6306801302896**
Option 4 ID : **6306801302895**
Status : **Answered**
Chosen Option : **2**
Marks : **2**

Q.3 Four word pairs have been given, out of which three are alike in some manner and one is different. Select the one that is different.

Ans
✗ 1. Boil : Boiler
✓ 2. Freezer : Refrigerator
✗ 3. Toast : Toaster
✗ 4. Cool : Air Conditioner

Question Type : **MCQ**
Question ID : **630680334956**
Option 1 ID : **6306801303078**
Option 2 ID : **6306801303079**
Option 3 ID : **6306801303077**
Option 4 ID : **6306801303080**
Status : **Answered**
Chosen Option : **2**
Marks : **2**

Q.4 If + means −, − means ×, × means ÷, ÷ means +, what will come in place of the (?)?
54 +16 − 3 ÷ 6 × 2 =?

Ans
✗ 1. 11
✓ 2. 9
✗ 3. 12
✗ 4. 7

Question Type : **MCQ**
Question ID : **630680334929**
Option 1 ID : **6306801302971**
Option 2 ID : **6306801302970**
Option 3 ID : **6306801302972**
Option 4 ID : **6306801302969**
Status : **Answered**
Chosen Option : **2**
Marks : **2**

Q.5 In what ratio must water be mixed with milk costing ₹12/L to obtain a mixture worth ₹8/L?

Ans
✔ 1. 1 : 2
✘ 2. 2 : 1
✘ 3. 3 : 2
✘ 4. 2 : 3

Question Type : **MCQ**
Question ID : **630680334960**
Option 1 ID : **6306801303095**
Option 2 ID : **6306801303096**
Option 3 ID : **6306801303093**
Option 4 ID : **6306801303094**
Status : **Answered**
Chosen Option : **4**
Marks : **0**

Q.6 If a person covers a distance of 90 km at a speed of 45 km/h and another distance of 150 km at a speed of 50 km/h, then his average speed for the whole journey is:

Ans
✘ 1. 47 km/h
✘ 2. 49 km/h
✔ 3. 48 km/h
✘ 4. 46 km/h

Question Type : **MCQ**
Question ID : **630680334977**
Option 1 ID : **6306801303162**
Option 2 ID : **6306801303163**
Option 3 ID : **6306801303161**
Option 4 ID : **6306801303164**
Status : **Answered**
Chosen Option : **4**
Marks : **0**

Q.7 Three of the following four are alike in a certain way and thus form a group. Which is the one that does NOT belong to that group?

Ans
✔ 1. YGE
✘ 2. EMH
✘ 3. LTO
✘ 4. SAV

Question Type : **MCQ**
Question ID : **630680334923**
Option 1 ID : **6306801302946**
Option 2 ID : **6306801302947**
Option 3 ID : **6306801302948**
Option 4 ID : **6306801302945**
Status : **Answered**
Chosen Option : **4**
Marks : **0**

Q.8 There is a leak at the bottom of a cistern. Due to this it takes 8 hours to fill the cistern. Had there not been a leak, it would have taken one hour less to fill the cistern. How much time does it take for the leak to completely empty the cistern?

Ans

✗ 1. $55\frac{1}{3}$ hours

✓ 2. 56 hours

✗ 3. 48 hours

✗ 4. 15 hours

Question Type : **MCQ**
Question ID : **630680334979**
Option 1 ID : **6306801303170**
Option 2 ID : **6306801303171**
Option 3 ID : **6306801303169**
Option 4 ID : **6306801303172**
Status : **Answered**
Chosen Option : **2**
Marks : **2**

Q.9 Find the value of (X) in the given equation.
35% of 1500 + X = 45% of 4200 – 320

Ans

✗ 1. 1012

✓ 2. 1045

✗ 3. 910

✗ 4. 980

Question Type : **MCQ**
Question ID : **630680334958**
Option 1 ID : **6306801303087**
Option 2 ID : **6306801303088**
Option 3 ID : **6306801303085**
Option 4 ID : **6306801303086**
Status : **Answered**
Chosen Option : **3**
Marks : **0**

Q.10 दिलेल्या अक्षर-समूहांच्या जोडीमध्ये असलेल्या संबंधाप्रमाणेच समान संबंध दर्शविणारा अक्षर-समूह दिलेल्या पर्यायांतून निवडा.

EUK : KAQ

ARH : GXN

Ans
✗ 1. GUR : JBX
✗ 2. ILO : OQU
✓ 3. OLD : URJ
✗ 4. DGI : JMN

Question Type : **MCQ**
Question ID : **630680334926**
Option 1 ID : **6306801302958**
Option 2 ID : **6306801302960**
Option 3 ID : **6306801302957**
Option 4 ID : **6306801302959**
Status : **Answered**
Chosen Option : **3**
Marks : **2**

Q.11 सोडवा : 15 + [18 – {4 + (16 – 5)}].

Ans
✗ 1. 17
✗ 2. 15
✗ 3. 21
✓ 4. 18

Question Type : **MCQ**
Question ID : **630680334957**
Option 1 ID : **6306801303082**
Option 2 ID : **6306801303081**
Option 3 ID : **6306801303084**
Option 4 ID : **6306801303083**
Status : **Answered**
Chosen Option : **4**
Marks : **2**

Q.12 A train travelling at a speed of 45 km/h crosses a pole in 24 sec. What is the length of the train?

Ans
✗ 1. 130 m
✗ 2. 125 m
✓ 3. 300 m
✗ 4. 150 m

Question Type : **MCQ**
Question ID : **630680334976**
Option 1 ID : **6306801303158**
Option 2 ID : **6306801303157**
Option 3 ID : **6306801303160**
Option 4 ID : **6306801303159**
Status : **Answered**
Chosen Option : **1**
Marks : **0**

Q.13 Read the given statements and conclusions carefully. You have to take the given statements to be true even if they seem to be at variance from commonly known facts. You have to decide which conclusion/s logically follow/s from the given statements.
Statements: All Horses are Grasses. All Grasses are Vegetables. All Rocks are Vegetables .
Conclusion 1: All Horses are Vegetables.
Conclusion 2: No Rock is a Grass.

Ans
✗ 1. Only Conclusion 2 follows.
✓ 2. Only Conclusion 1 follows.
✗ 3. Both Conclusions 1 and 2 follow.
✗ 4. Neither Conclusion 1 nor 2 follows.

Question Type : **MCQ**
Question ID : **630680334954**
Option 1 ID : **6306801303070**
Option 2 ID : **6306801303069**
Option 3 ID : **6306801303072**
Option 4 ID : **6306801303071**
Status : **Answered**
Chosen Option : **4**
Marks : **0**

Q.14 इंग्रजी वर्णक्रमावर आधारित दिलेल्या मालिकेत प्रश्नचिन्हाच्या (?) जागी काय यायला हवे?

SYE, QFI, OMM, ?

Ans
✓ 1. MTQ
✗ 2. NTP
✗ 3. MTP
✗ 4. NTQ

Question Type : **MCQ**
Question ID : **630680334928**
Option 1 ID : **6306801302965**
Option 2 ID : **6306801302968**
Option 3 ID : **6306801302967**
Option 4 ID : **6306801302966**
Status : **Answered**
Chosen Option : **2**
Marks : **0**

Q.15 इंग्रजी वर्णक्रमावर आधारित दिलेल्या मालिकेत प्रश्नचिन्हाच्या (?) जागी काय यायला हवे?

W, Y, C, E, I, K, ?

Ans
✗ 1. R
✗ 2. M
✓ 3. O
✗ 4. S

Question Type : **MCQ**
Question ID : **630680334927**
Option 1 ID : **6306801302962**
Option 2 ID : **6306801302961**
Option 3 ID : **6306801302963**
Option 4 ID : **6306801302964**
Status : **Answered**
Chosen Option : **3**
Marks : **2**

Q.16 **'ZC 11' is related to 'DG 121' in a certain way. In the same way, 'PS 13' is related to 'TW 169'. To which of the following is 'WZ 15' related following the same logic?**

Ans
✗ 1. AC 245
✗ 2. AQ 255
✓ 3. AD 225
✗ 4. BC 625

Question Type : **MCQ**
Question ID : **630680334955**
Option 1 ID : **6306801303074**
Option 2 ID : **6306801303075**
Option 3 ID : **6306801303073**
Option 4 ID : **6306801303076**
Status : **Answered**
Chosen Option : **3**
Marks : **2**

Q.17 दिलेली मालिका तर्कदृष्ट्या पूर्ण होण्यासाठी प्रश्नचिन्हाच्या (?) जागी खालीलपैकी कोणता पर्याय आला पाहिजे?
0, 3, 7, 12, 18, ?

Ans
✗ 1. 24
✗ 2. 23
✗ 3. 26
✓ 4. 25

Question Type : **MCQ**
Question ID : **630680334911**
Option 1 ID : **6306801302898**
Option 2 ID : **6306801302897**
Option 3 ID : **6306801302900**
Option 4 ID : **6306801302899**
Status : **Answered**
Chosen Option : **4**
Marks : **2**

Q.18 **Simplify $\{(723 + 1992)^2 - (723 - 1992)^2\}/(723 \times 1992)$.**

Ans
✗ 1. 7
✓ 2. 4
✗ 3. 6
✗ 4. 5

Question Type : **MCQ**
Question ID : **630680334959**
Option 1 ID : **6306801303092**
Option 2 ID : **6306801303089**
Option 3 ID : **6306801303091**
Option 4 ID : **6306801303090**
Status : **Answered**
Chosen Option : **1**
Marks : **0**

Q.19 **दिलेली मालिका तर्कदृष्ट्या पूर्ण होण्यासाठी प्रश्नचिन्हाच्या (?) जागी खालीलपैकी कोणता पर्याय आला पाहिजे?**
HI1, LM2, PQ4, ?

Ans
✗ 1. UV8
✗ 2. TV7
✓ 3. TU7
✗ 4. VU8

Question Type : **MCQ**
Question ID : **630680334909**
Option 1 ID : **6306801302890**
Option 2 ID : **6306801302889**
Option 3 ID : **6306801302891**
Option 4 ID : **6306801302892**
Status : **Answered**
Chosen Option : **1**
Marks : **0**

Q.20 **If the manufacturer gains 12%, the wholesale dealer gains 15% and the retailer 20%, then find the cost of production of a table, the retail price of which is ₹15,456.**

Ans
✗ 1. ₹20,000
✗ 2. ₹12,000
✓ 3. ₹10,000
✗ 4. ₹15,000

Question Type : **MCQ**
Question ID : **630680334972**
Option 1 ID : **6306801303144**
Option 2 ID : **6306801303142**
Option 3 ID : **6306801303141**
Option 4 ID : **6306801303143**
Status : **Answered**
Chosen Option : **2**
Marks : **0**

Q.21 A and B can together finish a work in 30 days. They worked together for 20 days and then B left. After another 20 days, A finished the remaining work. In how many days can A alone finish the work?

Ans
- ✗ 1. 50
- ✗ 2. 40
- ✗ 3. 54
- ✓ 4. 60

Question Type : **MCQ**
Question ID : **630680334978**
Option 1 ID : **6306801303166**
Option 2 ID : **6306801303165**
Option 3 ID : **6306801303167**
Option 4 ID : **6306801303168**
Status : **Answered**
Chosen Option : **4**
Marks : **2**

Q.22 At what rate percentage per annum will a certain sum of money double itself in 2 years, the interest being compounded annually? [Give your answer correct to 1 decimal place.]

Ans
- ✗ 1. 44.4%
- ✗ 2. 40.4%
- ✓ 3. 41.4%
- ✗ 4. 39.4%

Question Type : **MCQ**
Question ID : **630680334975**
Option 1 ID : **6306801303153**
Option 2 ID : **6306801303155**
Option 3 ID : **6306801303154**
Option 4 ID : **6306801303156**
Status : **Answered**
Chosen Option : **2**
Marks : **0**

Q.23 Read the given statements and conclusions carefully. You have to take the given statements to be true even if they seem to be at variance from commonly known facts. You have to decide which conclusion/s logically follow/s from the given statements.
Statements: All fingers are hands.
Some hands are legs.
All legs are toes.
Conclusion (I): All toes are fingers.
Conclusion (II): Some hands are toes.

Ans
✗ 1. Only conclusion (I) follows.
✗ 2. Both conclusions (I) and (II) follow.
✗ 3. Neither conclusion (I) nor (II) follows.
✓ 4. Only conclusion (II) follows.

Question Type : **MCQ**
Question ID : **630680334924**
Option 1 ID : **6306801302949**
Option 2 ID : **6306801302952**
Option 3 ID : **6306801302951**
Option 4 ID : **6306801302950**
Status : **Answered**
Chosen Option : **2**
Marks : **0**

Q.24 If a man bought 6 pencils for ₹5 and sold them at 5 pencils for ₹6, then the gain percentage is _____.

Ans
✗ 1. 41%
✗ 2. 43%
✗ 3. 42%
✓ 4. 44%

Question Type : **MCQ**
Question ID : **630680334973**
Option 1 ID : **6306801303148**
Option 2 ID : **6306801303146**
Option 3 ID : **6306801303147**
Option 4 ID : **6306801303145**
Status : **Answered**
Chosen Option : **4**
Marks : **2**

Q.25 Refer to the following letter, symbol series and answer the question. Counting to be done from left to right only.
(Left) H E & V % M Ω S @ Y $ L W T R # C U * £ J X Z > L I (Right)
How many such symbols are there each of which is immediately preceded by a vowel but NOT immediately followed by a vowel?

Ans
- ✗ 1. One
- ✗ 2. Four
- ✗ 3. Three
- ✓ 4. Two

Question Type : **MCQ**
Question ID : **630680334925**
Option 1 ID : **6306801302956**
Option 2 ID : **6306801302953**
Option 3 ID : **6306801302954**
Option 4 ID : **6306801302955**
Status : **Answered**
Chosen Option : **2**
Marks : **0**