Monday Dec. 14

Daily Assessment Task

Mathematical Processes
Model • Reason • Communicate

Choose the correct answer.

12.

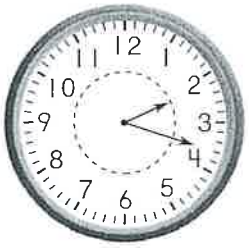

Apply This clock shows the time that Miss Grant went to work at the library. Which digital clock shows the same time as the clock to the right?
Circle a.m. or p.m.

○ 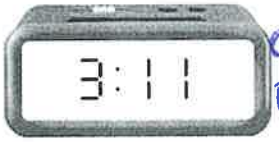

a.m. p.m.

○ 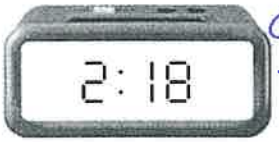

a.m. p.m.

○ 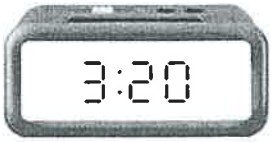

a.m. p.m.

13.

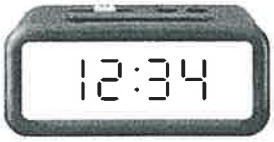

Representations Kyla started to read at the time shown on this digital clock. Which clock shows the same time?
Circle a.m. or p.m.

○ 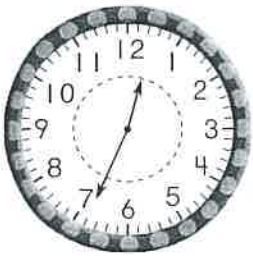
a.m. p.m.

○ 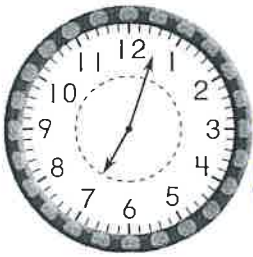
a.m. p.m.

○ 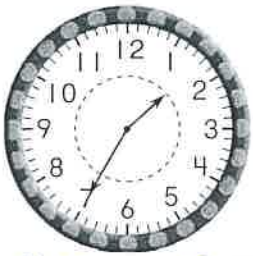
a.m. p.m.

14.

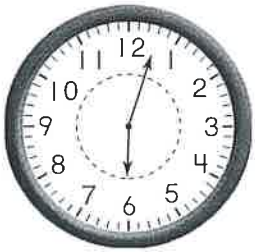

Ms. Avant ate breakfast.

○ 12:30 a.m. p.m.
○ 6:03 a.m. p.m.
○ 6:30 a.m. p.m.

TAKE HOME ACTIVITY • Name a time to the minute. Ask your child to describe where the clock hands point for this time.

© Houghton Mifflin Harcourt Publishing Company

Mon. Dec. 14

Fill in the bubble for the correct answer choice. **TEXAS Test Prep**

9.

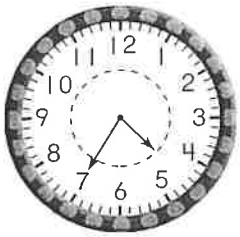

The clock shows the time that music class starts. At what time does music class start? TEKS 2.9.G

- ○ 7:25 a.m.
- ○ 4:35 a.m.
- ○ 4:35 p.m.

10.

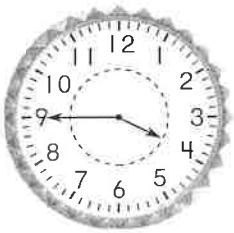

Luke started soccer practice at the time shown on the clock. Which clock shows this same time? TEKS 2.9.G

- ○ 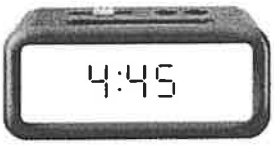 a.m. p.m.
- ○ 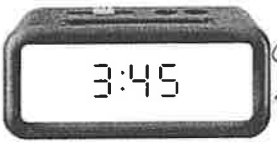 a.m. p.m.
- ○ 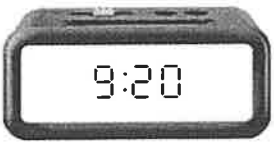 a.m. p.m.

11.

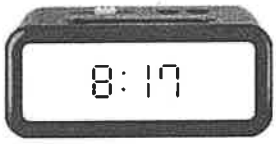

The train arrives to the station at the time shown on the digital clock. Which clock shows this same time? TEKS 2.9.G

- ○ 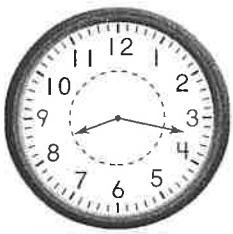
- ○ 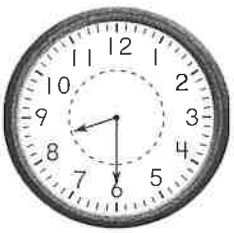
- ○ 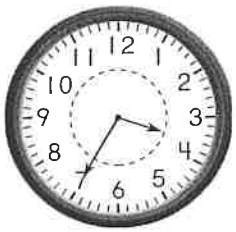

12.

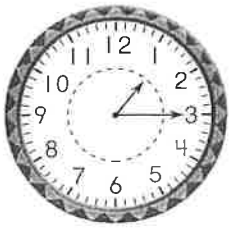

Art class started at the time shown on the clock. At what time did art class start? TEKS 2.9.G

- ○ 1:15 p.m.
- ○ 1:15 a.m.
- ○ 5:10 p.m.

© Houghton Mifflin Harcourt Publishing Company