CS 211: Computer Architecture, Fall 2020
Programming Assignment 2: Graph Algorithms in C (150 points)

Instructor: Prof. Santosh Nagarakatte

Due: October 9, 2020 at 5pm Eastern Time.

Introduction

In this assignment, you will improve your C programming skills by implementing graph algorithms. First, you represent a graph data structure in C by representing undirected and weighted directed graphs. Second, you implement two simple graph traversal algorithms – breadth-first search (BFS) and depth-first search (DFS). Third, you will use the DFS traversal to single-source shortest path computation in directed acyclic graphs (DAGs). Lastly, you will implement Dijkstra's shortest path algorithm that is not limited to DAGs and can be used to find single-source shortest paths in all directed graphs that have no edges with negative weights. Your program must follow the input-output guidelines listed in each section **exactly**, with no additional or missing output.

No cheating or copying will be tolerated in this class. Your assignments will be automatically checked with plagiarism detection tools that are powerful. Hence, you should not look at your friend's code or use any code from the Internet or other sources such as Chegg/Freelancer. All violations will be reported to office of student conduct. See Rutgers academic integrity policy at: `http://academicintegrity.rutgers.edu/`

First: Undirected Graph Representation (20 Points)

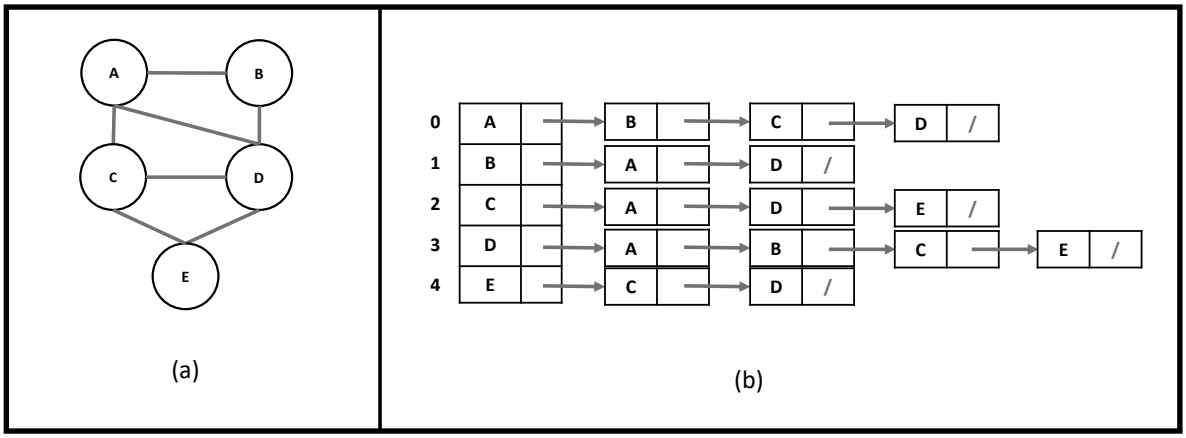

Figure 1: (a) An undirected graph G (b) Adjacency list representation of graph G.

Graphs are a widely used data structure in CS with applications in computer networks, circuits, and neural networks. A graph consists of vertices that are connected by edges. If edges have a direction associated with them, such graphs are called directed graphs. If the edges do not have any direction associated with them, such graphs are called undirected graphs.

Consider the undirected graph in Figure 1(a) used to model roads between different intersections in a city. In this example, a vertex represents an intersection. An edge models a road between a pair of intersections. A pair of vertices are adjacent if an edge connects them. For example, in Figure 1(a) the vertex pair `(A,B)` is adjacent. Further, the degree of a vertex V is defined as the number of vertices adjacent to it. For example, in Figure 1(a), vertex `E` has a degree of 2 since it is adjacent to vertex C and D.

There exist several standard ways to represent a graph on a computer. In this programming assignment, we are going to use the adjacency list representation. In the adjacency list representation, each vertex stores a linked list of its adjacent vertices. Figure 1(b) illustrates the adjacency list representation of the undirected graph from Figure 1(a).

In this part, you write a program that will read an undirected graph from a file. Store it in an adjacency list representation and then answer simple graph queries.

Input-Output format: Your program will take two file names as its command-line input. The first file includes the undirected graph. Your program reads the contents of this file and constructs the graph data structure. The first line in this file provides the number of vertices in the graph. Next, each line contains the name of each vertex in the graph. Afterwards, each following line includes information about an edge in the graph. Each edge is described by the name of its pair of vertices, separated by a space.

The second file includes queries on the constructed graph. Each line contains a separate query that starts with the query type and a vertex, separated by a space. There are two query types. Degree queries start with the letter 'd', followed by a space and the vertex's name, which is a string. Upon processing a degree query, your program must print out the queried vertex's degree, followed by a newline character. Adjacency queries start with the letter 'a', followed by a space and the vertex's name. Upon processing an adjacency query, your program must print out the vertices adjacent to the queried vertex, each vertex separated by a space and finally, a newline character. When you print the results of the adjacency query, the results have to be sorted lexicographically.

Example Execution:

Let's assume we have the following graph and query file:

```
graph.txt
5
A
B
C
D
E
A B
A C
A D
B D
C D
C E
```

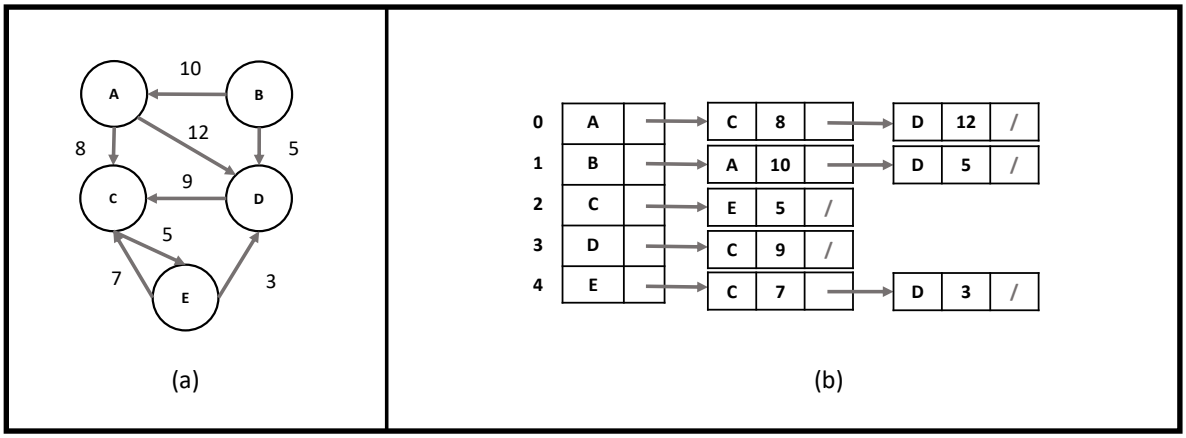

Figure 2: (a) A weighted directed graph G (b) Adjacency list representation of graph G.

```
D E

query.txt:
d E
a C
d A
a A
```

Then the result will be:

```
$./first graph.txt query.txt
2
A D E
3
B C D
```

We will not give you improperly formatted files. You can assume all your input files will be in proper format, as stated above.

Second: Weighted Directed Graph Representation (10 Points)

Consider the example graph in Figure 1(a). While this graph models the existence of a road between a pair of intersections, it doesn't capture the distance between them. Further, some roads may not be bidirectional, which cannot be modeled using an undirected graph. In this part, we write a program to store and query a weighted directed graph. In a weighted graph, we attribute a numeric value to each edge. Figure 2(a) shows a weighted directed graph. As shown in Figure 2(a), note that in a a directed graph, the inclusion of edge `(A,C)` does not imply the existence of edge `(C,A)`. Figure 2(b) visualizes the adjacency list representation of the weighted directed graph in Figure 2(a).

In this part, you write a program that will read a weighted directed graph from a file. Store it in an adjacency list representation and then answer simple graph queries.

Input-Output format: Your program will take two file names as its command-line input. The first file includes the weighted directed graph. Your program reads the contents of this file and constructs the graph data structure. The first line in this file provides the number of vertices in the graph. Next, each line contains the name of each vertex in the graph. Afterwards, each following line includes information about a weighted directed edge in the graph. Each weighted edge is described by the name of its pair of vertices, followed by the edge weight, separated by a space. For example, `B A 10` defines a directed edge from vertex `B` to vertex `A` with an edge weight of 10.

The second file includes queries on the constructed graph. Each line contains a separate query that starts with the query type and a vertex, separated by a space. There are three query types. Out-degree queries start with the letter 'o', followed by a space and the vertex's name. Upon processing an out-degree query, your program must print out the queried vertex's out-degree[1], followed by a newline character. In degree queries start with the letter 'i', followed by a space and the vertex's name. Upon processing an in degree query, your program must print out the queried vertex's in degree[2], followed by a newline character. Adjacency queries start with the letter 'a', followed by a space and the vertex's name. Upon processing an adjacency query, your program must print out the vertices adjacent to the queried vertex, each vertex separated by a space and finally, a newline character. When you print the results of the adjacency query, the results have to be sorted lexicographically.

Example Execution:

Let's assume we have the following graph and query file:

```
graph.txt
5
A
B
C
D
E
B A 10
A C 8
A D 12
B D 5
C E 5
D C 9
E C 7
E D 3

query.txt:
o E
a C
i E
a A
```

[1]The number of edges directed out of a vertex in a directed graph.

[2]The number of edges directed towards a vertex in a directed graph.

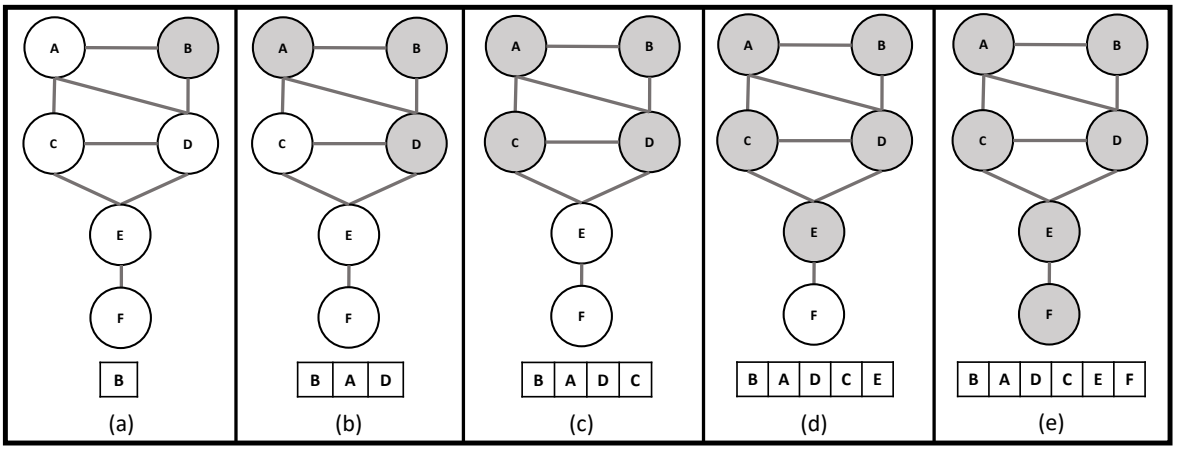

Figure 3: This figure illustrates an undirected graph and the BFS traversal steps of the graph starting from source vertex B.

```
a E
```

Then the result will be:

```
$./second graph.txt query.txt
2
E
1
C D
C D
```

We will not give you improperly formatted files. You can assume all your input files will be in proper format, as stated above.

Third: Breadth-first Search (BFS) (20 points)

In this part, you will implement the bread-first search (BFS) graph traversal algorithm. For a given input graph `G=(V,E)` and a source vertex `s`, BFS starts exploring the edges of `G` until it discovers all vertices reachable from the source vertex. During a BFS search, we start by visiting the adjacent vertices to the source vertex, processing them, and subsequently exploring vertices in order of edge distance (*i.e.*, the smallest number of edges) from it. Figure 3 shows an example graph and its BFS traversal starting from source vertex `B`. Note that the vertices are processed in order of their distance from the source[3].

You will write a program that will read an undirected graph from a file using your implementation from part 1 and perform BFS starting from different source vertices.

Input-Output format: Your program will take two file names as its command-line input. The first file includes the undirected graph. This file is similar to the graph file from part 1. Your

[3]For more information on BFS and example pseudocode, see `https://en.wikipedia.org/wiki/Breadth-first_search`

program reads the contents of this file and constructs the graph data structure. The first line in this file provides the number of vertices in the graph. Next, each line contains the name of each vertex in the graph. Afterwards, each following line includes information about an edge in the graph. Each edge is described by the name of its pair of vertices, separated by a space.

The second file includes BFS queries on the constructed graph. Each line contains a different BFS query specifying a source vertex for the BFS. Your program must read the source vertex, perform a BFS traversal on the constructed graph using the chosen source vertex, and print out the graph vertices in order of BFS processing. Each vertex is separated by a space and finally, a newline character.

Example Execution:

Let's assume we have the following graph and query file:

```
graph.txt
6
A
B
C
D
E
F
A B
A C
A D
B D
C D
C E
D E
E F

query.txt:
B
E
```

Then the result will be:

```
$./third graph.txt query.txt
B A D C E F
E C D F A B
```

We will not give you improperly formatted files. You can assume all your input files will be in proper format, as stated above.

You have traverse the immediate children of a node in a lexicographic order. For example, if A node has three edges to nodes B, C, and D, then the BFS will process B first, then C, and finally D. This requirement ensures that every graph has a single unique BFS traversal for

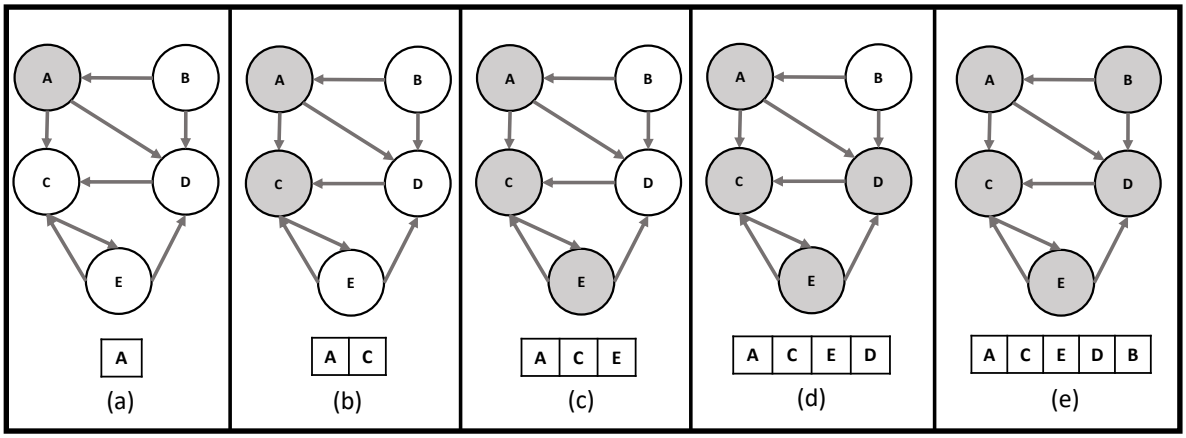

Figure 4: This figure illustrates a directed graph and its DFS traversal steps starting from vertex A.

a given source vertex. You can easily satisfy this requirement by maintaining the adjacency list in a lexicographically sorted order.

Fourth: Depth-first Search (DFS) (20 points)

In this part, you will implement the depth-first search (DFS) graph traversal algorithm. For a given input graph `G=(V,E)`, DFS visits an unvisited vertex `v`. At each step in DFS, we choose an unvisited vertex adjacent to the most recently discovered vertex. We continue this process until all vertices reachable from `v` are discovered. If any undiscovered vertices remain, we choose one of them and repeat the above process until all vertices are discovered. For example, Figure 4 illustrates a DFS traversal of the example graph in Figure 2(a) [4].

In this part, you write a program that will read a directed graph from a file using your implementation from part 2 and perform a DFS traversal, printing out the graph vertices in order of DFS vertex visit. When you are choosing a vertex to visit next among the adjacent children, you have to pick the vertex that is not visited yet and occurs first in the lexicographic order.

Input-Output format: Your program will take a file name as its command-line input. This file includes a directed graph, and it follows the same format from part 2. Your program reads the contents of this file and constructs the graph data structure. The first line in this file provides the number of vertices in the graph. Each following line includes information about a weighted directed edge in the graph. Each weighted edge is described by the name of its pair of vertices, followed by the edge weight, separated by a space. Your program must read and construct this graph, perform a DFS traversal, and print out the graph vertices in order of DFS visitation. Each vertex is separated by a space and, finally, a newline character.

Example Execution:

Let's assume we have the following graph input file:

[4] For more information on DFS and example pseudocode, see `https://en.wikipedia.org/wiki/Depth-first_search`

```
graph.txt
5
A
B
C
D
E
B A 10
A C 8
A D 12
B D 5
C E 5
D C 9
E C 7
E D 3
```

Then the result will be:

```
$./fourth graph.txt
A C E D B
```

We will not give you improperly formatted files. You can assume all your input files will be in proper format, as stated above.

Hints and Suggestions

- In a DFS traversal, each vertex is processed at most once. A DFS traversal will visit all graph vertices even when the graph is disconnected. Make sure your program works correctly in such cases.
- You may have noticed that your program can safely ignore the graph edge weights in this part. However, this part's solution is going to be used in part 5, which requires reading graph weights. Hence reusing part 2's solution for weighted directed graphs is recommended in programming this part of the assignment.
- When visiting graph vertices, visit them based on lexicographical ordering.

Fifth: Single-source Shortest Path in a Directed Acyclic Graph (DAG) (40 points)

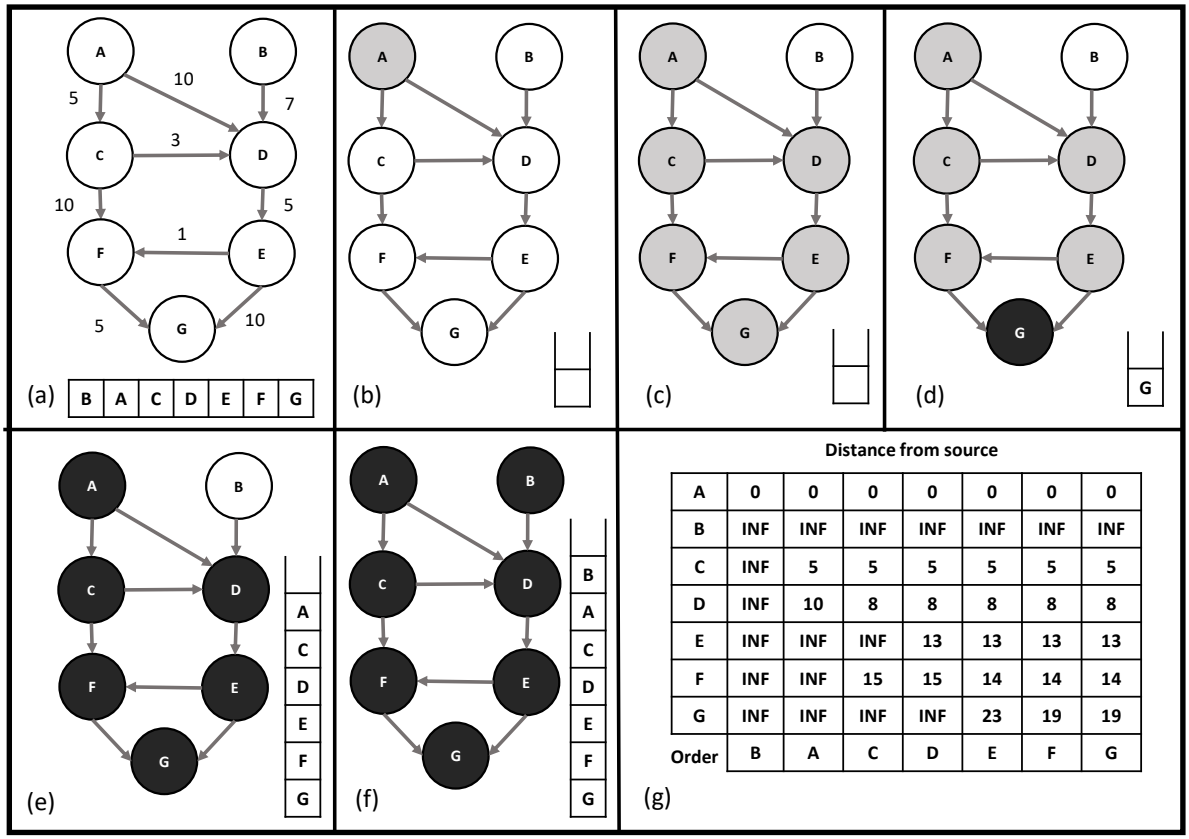

Figure 5: This figure illustrates a directed graph and the steps involved in identifying its topological sort

Given a weighted directed graph `G=(V,E)` and the source vertex `s`, the single-source shortest path problem's goal is to identify the shortest path from the source vertex to all vertices in the graph. For example, finding the shortest path from our home to different adjacent cities can be modeled as a single-source shortest path problem with our home being the source vertex.

Depending on the input graphs type, a single-source shortest path problem can be solved using different algorithms that vary in asymptotic running time and complexity. For example, the BFS algorithm from part 3 is sufficient to solve the single-source shortest path problem for unweighted

graphs. However, we need other algorithms to solve the single-source shortest path problem in weighted graphs[5].

In this part, your task is to write a program to solve the single-source shortest path problem for a type of directed called directed acyclic graphs (DAG). A DAG is a directed graph with no cycles[6].

The single-source shortest problem in DAGs can be solved by visiting the DAG's vertices in a topologically sorted order and updating the shortest path of the visited vertex's adjacent vertices. You must use the DFS traversal from part 4 to topologically sort the DAG.

Algorithm 1 shows the steps to compute the single source path for the graph `G` and source vertex `src`. The algorithm maintains a distance array that is initially set to infinity for all vertices except the source vertex. `distance[u]` contains the shortest path from the source vertex to vertex`u` at the end of the algorithm or infinity if no path between `src` and `u` exists.

A topological sorting of the a DAG `G(V,E)` is an ordering of its vertices, `T` such that for every directed `(u,v)`, vertex `u` appears before vertex `v` in its topological ordering. For example, Figure 5(a) shows an example DAG and its topological sort. Figure 5(b-f) illustrates the steps taken by the DFS inspired algorithm[7] to compute the topological ordering of the DAG by using a stack. Lastly,

[5]For more information on graph shortest path problems, see `https://en.wikipedia.org/wiki/Shortest_path_problem`

[6]For more information on DAGs, see `https://en.wikipedia.org/wiki/Directed_acyclic_graph`

[7]see `https://en.wikipedia.org/wiki/Topological_sorting` for pseudocode

Algorithm 1: Single-source shortest path algorithm for DAGs

```
procedure DAG-SSP(G, src)
    T ← TopologicalSort(G)
    foreach vertex v in Graph G do
        distance[v] ← inf
    end
    distance[src] ← 0
    foreach vertex u in topologically sorted order T do
        foreach vertex v ∈ u.Adjacent do
            if distance[v] > distance[u] + weight(u, v) then
                distance[v] ← distance[u] + weight(u, v)
        end
    end
```

Figure 5(g) shows updates to the distance array by using algorithm Algorithm 1 on the DAG from Figure 5(a).

Input-Output format: Your program will take two file names as its command-line input. This first file includes a DAG, and it follows the same format from parts 2 and 4. Your program reads the contents of this file and constructs the graph data structure. The first line in this file provides the number of vertices in the DAG. Each following line includes information about a weighted directed edge in the DAG. Each weighted edge is described by the name of its pair of vertices, followed by the edge weight, separated by a space. Your program must read and construct this DAG,

The second file includes single source shortest path queries on the constructed DAG. Each line contains a different single-source shortest path query by specifying a source vertex. Your program must read the source vertex, perform the single source shortest path algorithm using the provided source vertex, and print out each of vertex in the DAG in lexicographic ordering, followed by the length of the shortest path to that vertex, and a newline character. Note that an additional newline character follows the last vertex in DAG. Further, your program must detect if the input graph is not a DAG. In such cases, your program simply prints out CYCLE, followed by a newline character.

Example Execution:

Let's assume we have the following graph input file:

```
graph.txt
7
A
B
C
D
E
F
G
A D 10
A C 5
```

```
B D 7
C D 3
D E 5
E F 1
C F 10
E G 10
F G 5
```

```
query.txt
A
G
```

Then the result will be:

```
$./fifth graph.txt query.txt
A 0
B INF
C 5
D 8
E 13
F 14
G 19

A INF
B INF
C INF
D INF
E INF
F INF
G 0
```

For the scenario when the input graph is not a DAG:

```
not_dag.txt
2
CA
NJ
NJ CA 3000
CA NJ 3100

query.txt
CA
```

Then the result will be:

```
$./fifth not_dag.txt query.txt
CYCLE
```

We will not give you improperly formatted files. You can assume all your input files will be in proper format, as stated above.

Hints and Suggestions

- The shortest path from the source vertex to itself is 0.
- The shortest path from the source vertex to any unreachable vertex is infinity. In the output, we represent infinity with INF, as shown in the example execution.
- You can use `INT_MAX` from `<limits.h>` to represent infinity in your program. The input DAGs will not contain edges with weights larger than `INT_MAX`. Further, you may safely assume that the shortest paths do not overflow.
- Edge weights can be negative numbers.

Sixth: Dijkstra's Shortest Path Algorithm (40 points)

In this part, we implement Dijkstra's Algorithm. This algorithm solves the single-source shortest path problem for graphs with nonnegative edge weights. The key idea behind Dijkstra's algorithm is to maintain a set of vertices whose final shortest path from the source vertex has been determined. This set starts empty, and at each iteration of the algorithm, we add the next vertex by extracting it from a min-priority queue of vertices. For more information on Dijkstra's shortest path algorithm, see `https://bit.ly/3hToIy5`.

Input-Output format: Your program will take two file names as its command-line input. This first file includes a weighted directed graph, and it follows the same format from parts 2 and 4. Your program reads the contents of this file and constructs the graph data structure. The first line in this file provides the number of vertices in the graph. Each following line includes information about a weighted directed edge in the graph. Each weighted edge is described by the name of its pair of vertices, followed by the edge weight, separated by a space. Your program must read and construct this graph,

The second file includes single source shortest path queries on the constructed each. Each line contains a different single-source shortest path query by specifying a source vertex. Your program must read the source vertex, perform Dijkstra's single-source shortest path algorithm using the provided source vertex, and print out each of vertex in the graph in lexicographical ordering, followed by the length of the shortest path to that vertex, and a newline character. Note that an additional newline character follows the last vertex in DAG.

Example Execution:

Let's assume we have the following graph input file:

```
graph.txt
5
A
B
C
```

```
D
E
B A 10
A C 8
A D 12
B D 5
C E 5
D C 9
E C 7
E D 3

query.txt:
A
E
```

Then the result will be:

```
$./sixth graph.txt query.txt
A 0
B INF
C 8
D 12
E 13

A INF
B INF
C 7
D 3
E 0
```

We will not give you improperly formatted files. You can assume all your input files will be in proper format, as stated above. Further, all input graphs edges are nonnegative for this part.

Hints and Suggestions

- Depending on the priority queue's implementation, the asymptotic running time of Dijkstra's algorithm varies. For the this programming assignment, using a simple array-based priority queue is acceptable.

Structure of your submission folder

All files must be included in the `pa2` folder. The `pa2` directory in your tar file must contain 6 subdirectories, one each for each of the parts. The name of the directories should be named first through sixth (in lower case). Each directory should contain a c source file, a header file (if you use it) and a Makefile. For example, the subdirectory first will contain, first.c, and any additional .c or .h (if you create one) and Makefile (the names are case sensitive). If you're attempting the extra credit part, include one additional subdirectory, named seventh.

```
pa2
|- first
   |-- first.c
   |-- <additional .c .h files> (if used)
   |-- Makefile
|- second
   |-- second.c
   |-- <additional .c .h files> (if used)
   |-- Makefile
|- third
   |-- third.c
   |-- <additional .c .h files> (if used)
   |-- Makefile
|- fourth
   |-- fourth.c
   |-- <additional .c .h files> (if used)
   |-- Makefile
|- fifth
   |-- fifth.c
   |-- <additional .c .h files> (if used)
   |-- Makefile
|- sixth
   |-- sixth.c
   |-- <additional .c .h files> (if used)
   |-- Makefile
```

Submission

You have to e-submit the assignment using Canvas. Your submission should be a tar file named `pa2.tar`. To create this file, put everything that you are submitting into a directory (folder) named `pa2`. Then, `cd` into the directory containing `pa2` (that is, `pa2`'s parent directory) and run the following command:

```
tar cvf pa2.tar pa2
```

To check that you have correctly created the tar file, you should copy it (`pa2.tar`) into an empty directory and run the following command:

```
tar xvf pa2.tar
```

This should create a directory named `pa2` in the (previously) empty directory.

The `pa2` directory in your tar file must contain 6 subdirectories, one each for each of the parts. The name of the directories should be named first through ninth (in lower case). Each directory should contain a c source file, a header file and a make file. For example, the subdirectory first will contain, first.c, first.h and Makefile (the names are case sensitive).

AutoGrader

We provide the AutoGrader to test your assignment. AutoGrader is provided as pa2_autograder.tar. Executing the following command will create the autograder folder.

```
$tar xvf pa2_autograder.tar
```

There are two modes available for testing your assignment with the AutoGrader.

First mode

Testing when you are writing code with a `pa2` folder

(1) Lets say you have a `pa2` folder with the directory structure as described in the assignment.

(2) Copy the folder to the directory of the autograder

(3) Run the autograder with the following command

python pa2_auto_grader.py

It will run your programs and print your scores.

Second mode

This mode is to test your final submission (i.e, pa2.tar)

(1) Copy pa2.tar to the auto_grader directory

(2) Run the auto_grader with pa2.tar as the argument.

The command line is

python pa2_auto_grader.py pa2.tar

Scoring

The autograder will print out information about the compilation and the testing process. At the end, if your assignment is completely correct, the score will something similar to what is given below.

```
You scored
5.0  in  second
10.0  in  fourth
10.0  in  third
20.0  in  sixth
20.0  in  fifth
10.0 in  first
Your TOTAL SCORE =  75.0/75.0
Your assignment will be graded for another 75 points with test cases not given to you
```

Grading Guidelines

This is a large class so that necessarily the most significant part of your grade will be based on programmatic checking of your program. That is, we will build the binary using the Makefile and source code that you submitted, and then test the binary for correct functionality against a set of inputs. Thus:

- **You should not see or use your friend's code either partially or fully. We will run state of the art plagiarism detectors. We will report everything caught by the tool to Office of Student Conduct**.
- You should make sure that we can build your program by just running `make`.
- Your compilation command with gcc should include the following flags: **-Wall -Werror -fsanitize=address -std=c11**
- You should test your code as thoroughly as you can. For example, programs should *not* crash with memory errors.
- Your program should produce the output following the example format shown in previous sections. Any variation in the output format can result **in up to 100% penalty**. Be especially careful to not add extra whitespace or newlines. That means you will probably not get any credit if you forgot to comment out some debugging message.
- **Your folder names in the path should have not have any spaces. Autograder will not work if any of the folder names have spaces.**

Be careful to follow all instructions. If something doesn't seem right, ask on Piazza or visit during office hours.