A) 1.00±0.00

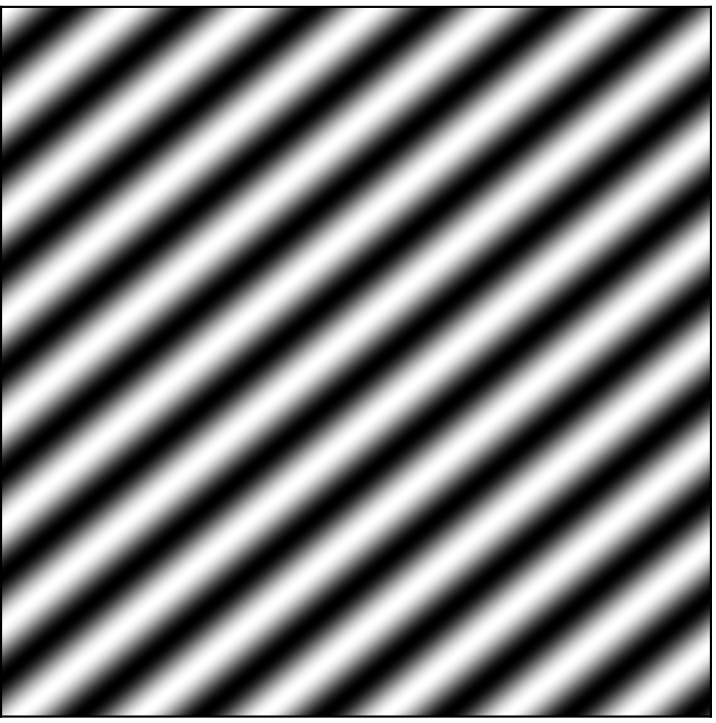

B) 0.00±0.06

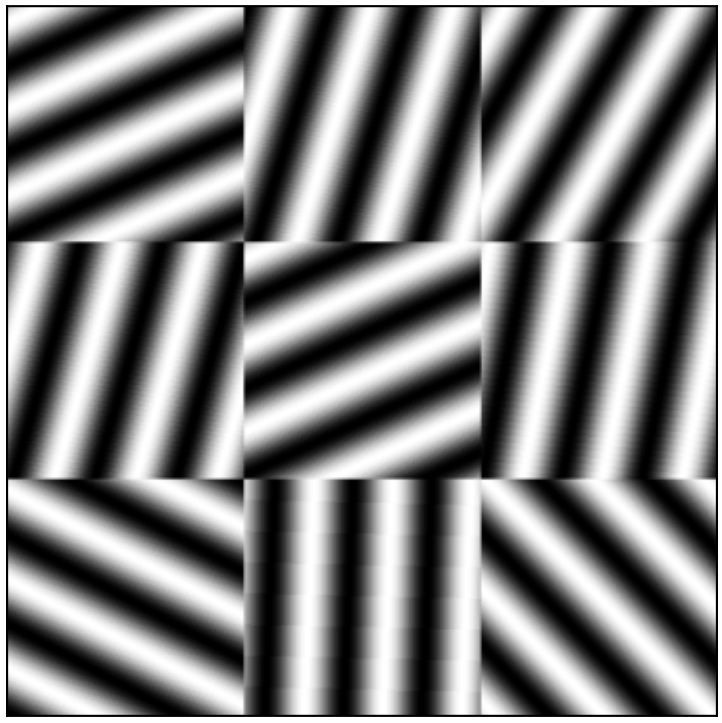

C) -1.00±0.00

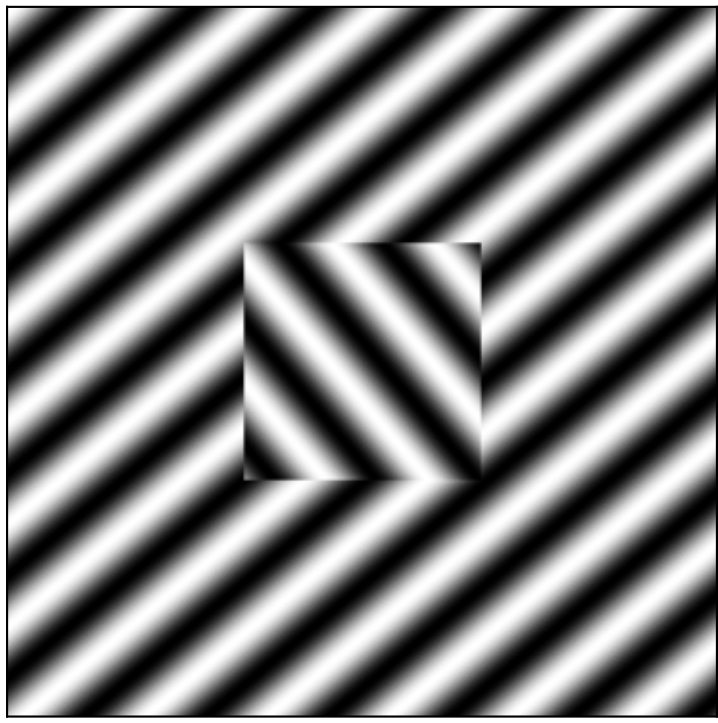

D) 1.00±0.00

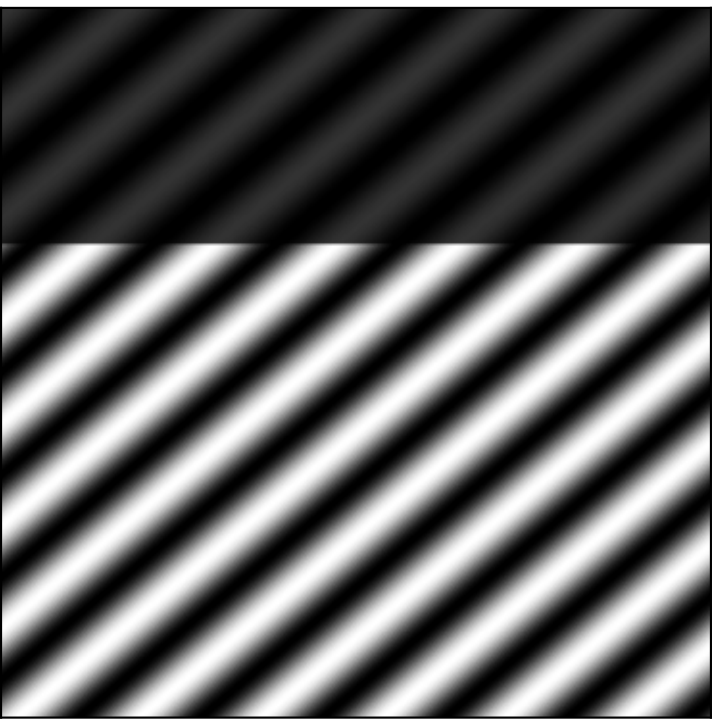

E) 0.00±0.09

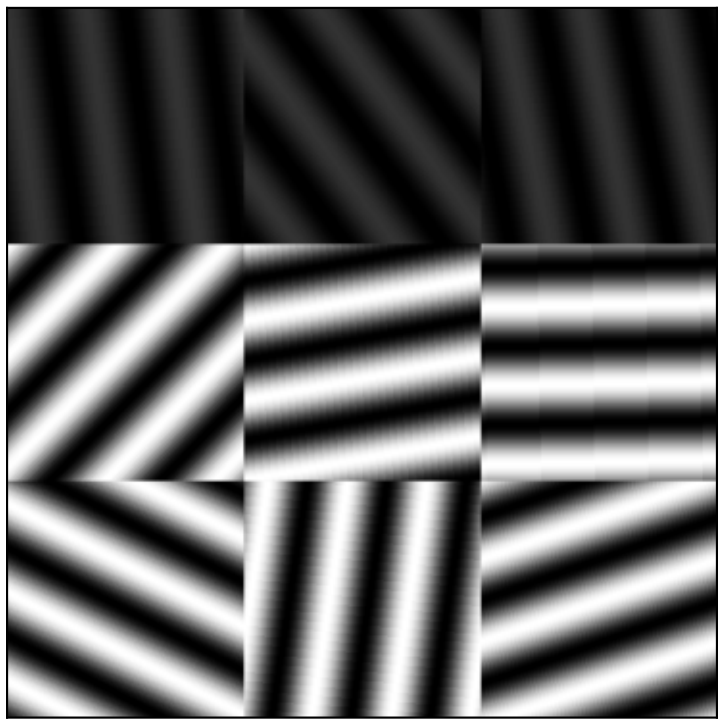

F) -1.00±0.00

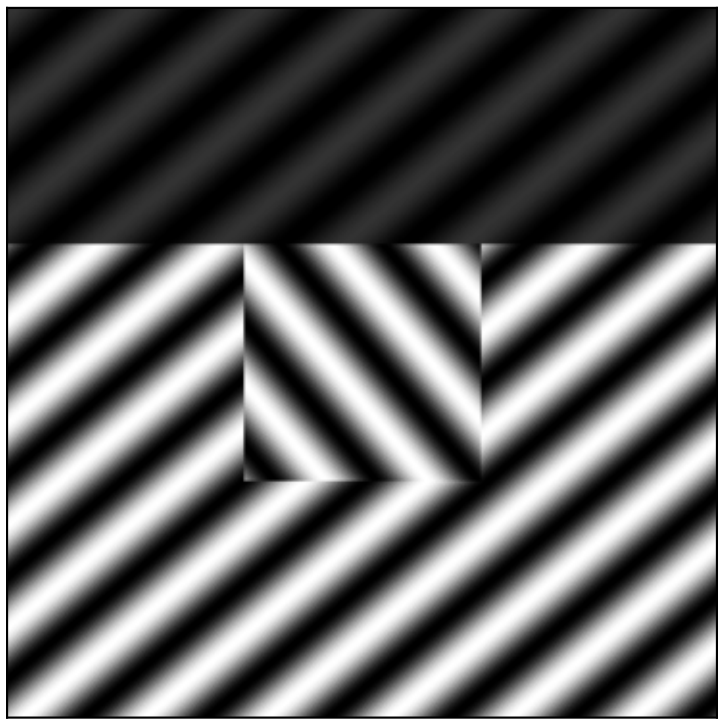

G) 0.95±0.00

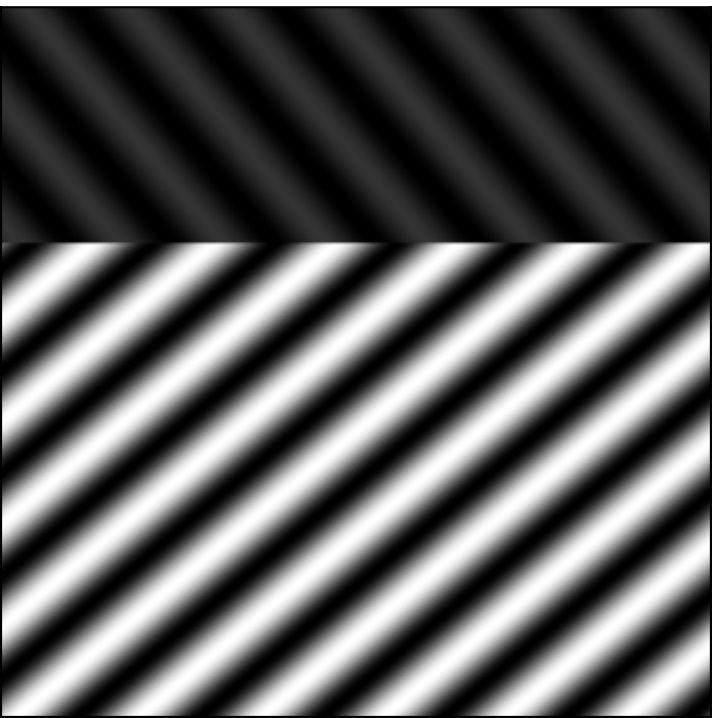

H) 0.74±0.00

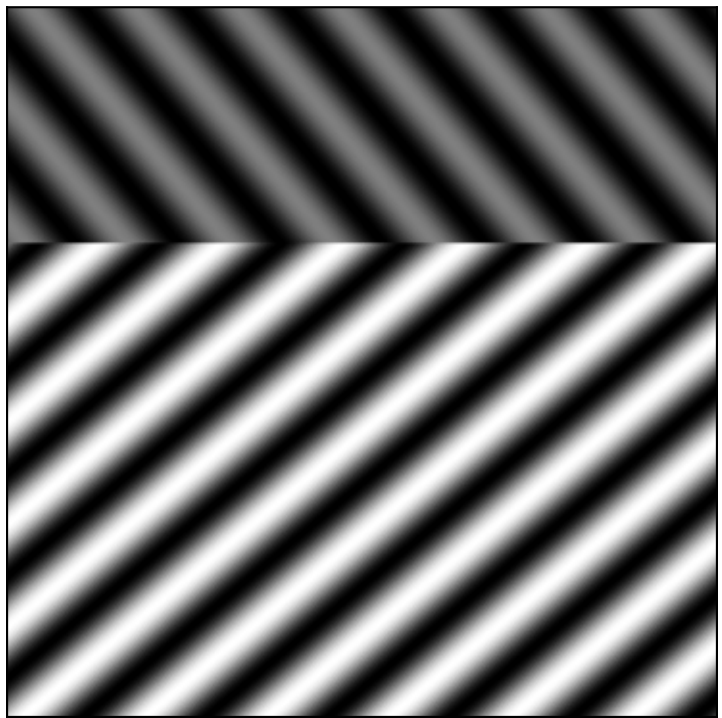

I) 0.25±0.00

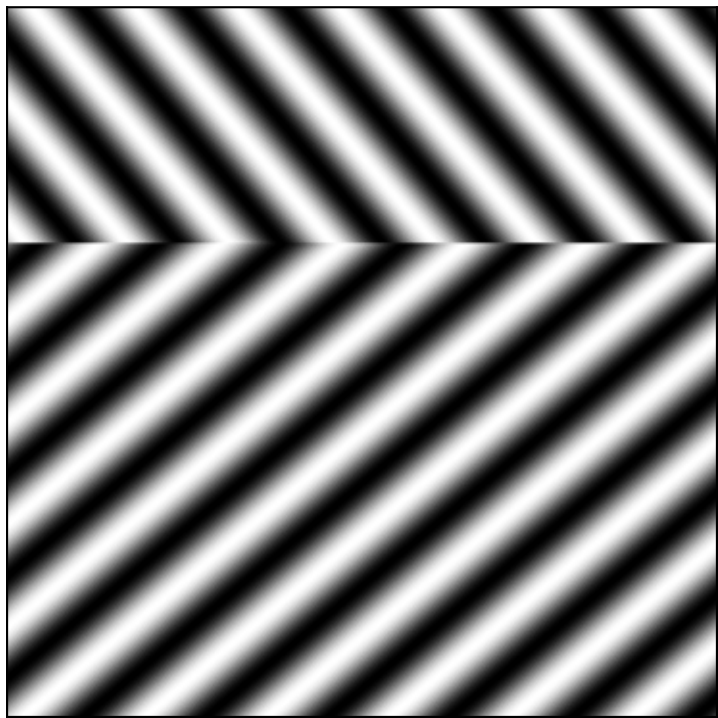