2. The block programming sequence shown below guides a spaceship to collect **10** stars. Among the following four grid maps, which one represents the correct map layout that matches this program? *

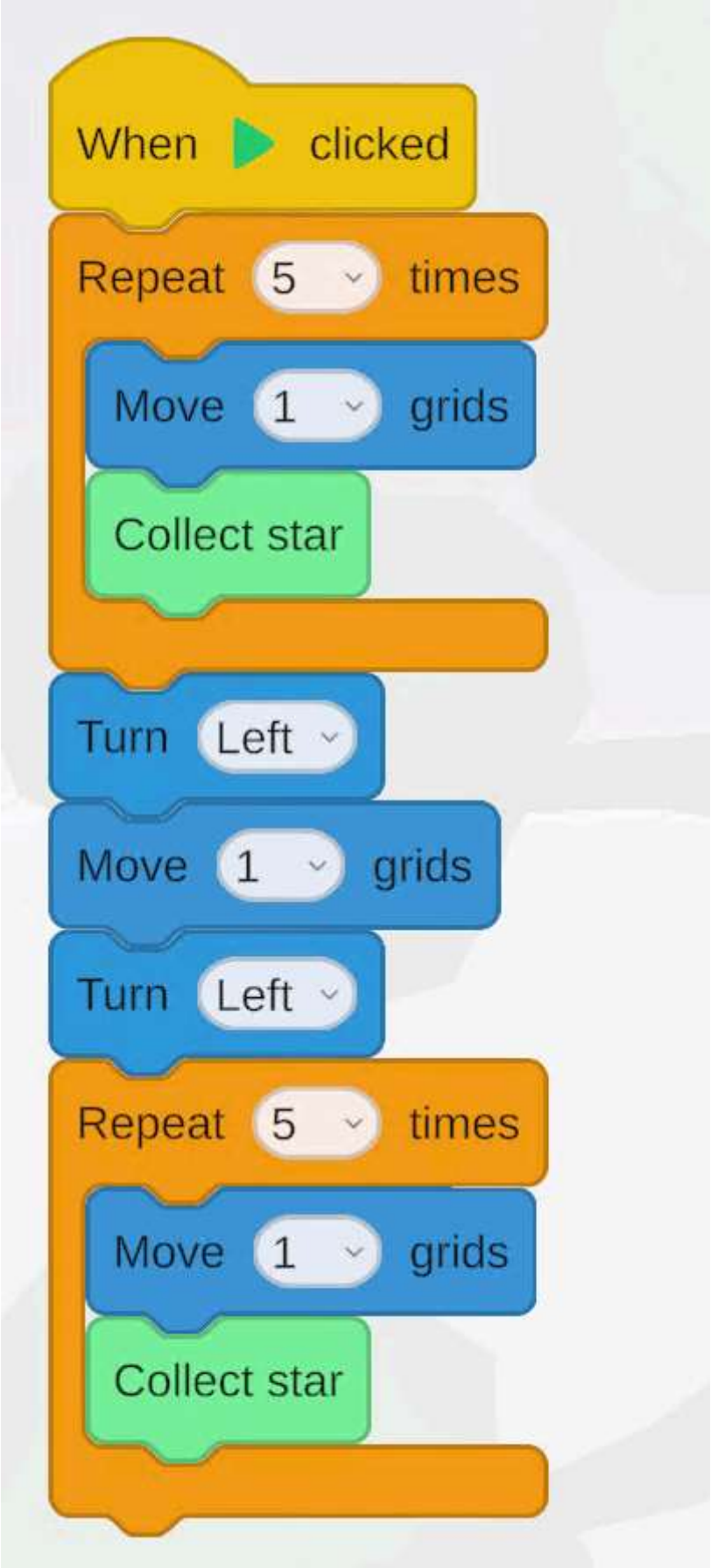

Mark only one oval.

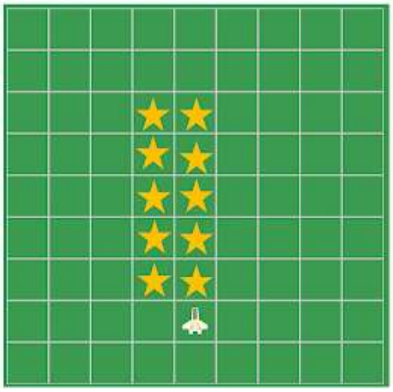

Option 1

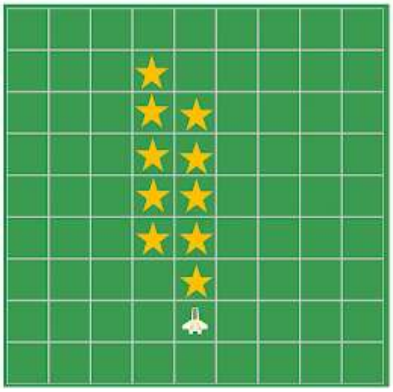

Option 2

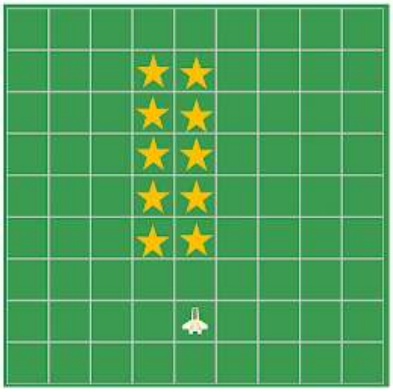

Option 3

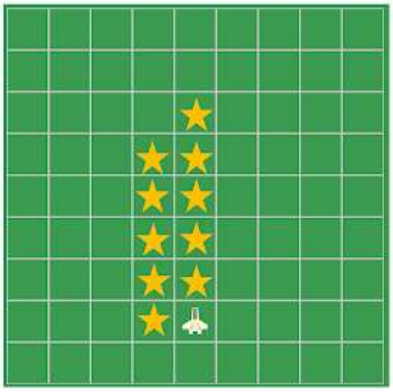

Option 4

I don't know

3. The block programming sequence shown below guides a spaceship to collect **1** stars. Among the following four grid maps, which one represents the correct map layout that matches this program? *

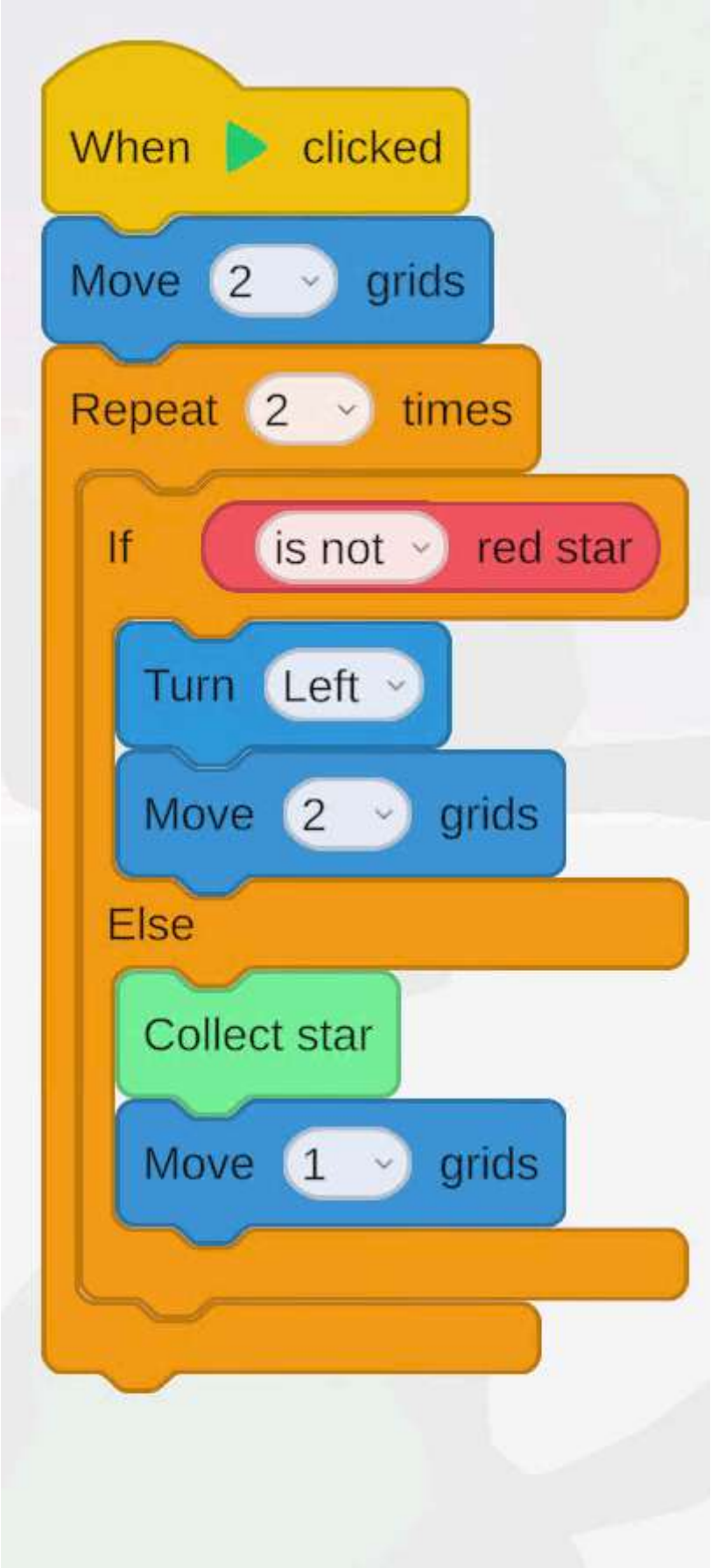

Mark only one oval.

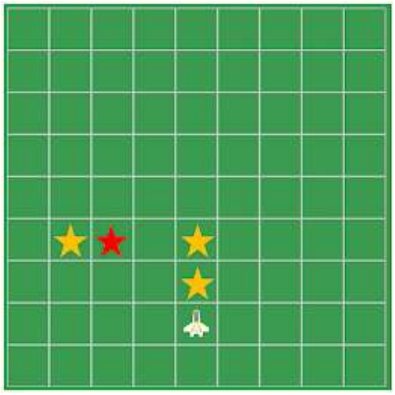

Option 1

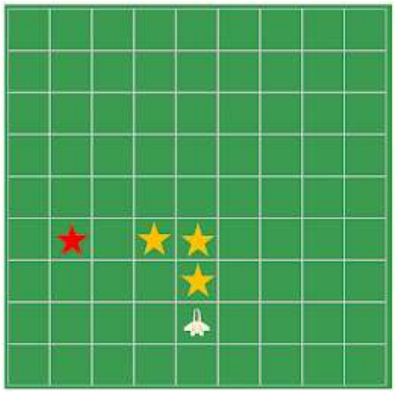

Option 2

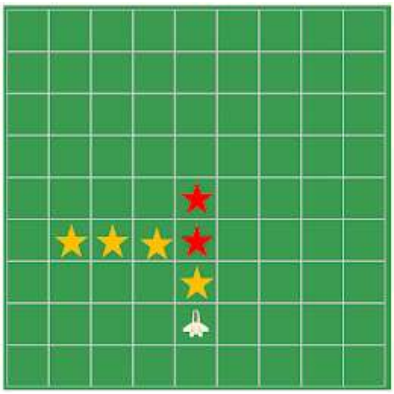

Option 3

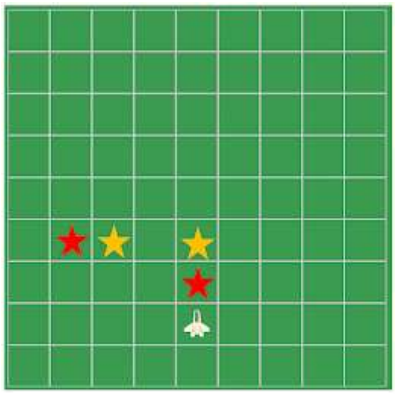

Option 4

I don't know

This content is neither created nor endorsed by Google.

Google Forms