Nama: Rian Ardiansyah

NPM: 06.2018.1.06951

Tugas Week 8 Teori Graf Kelas V

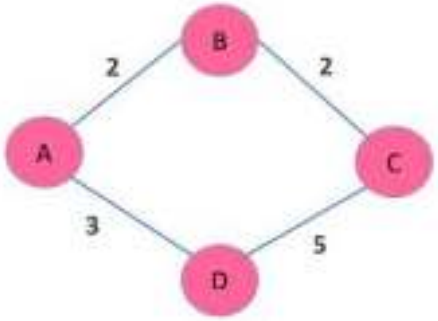

- Rute terbaik A→C?

Jawab:

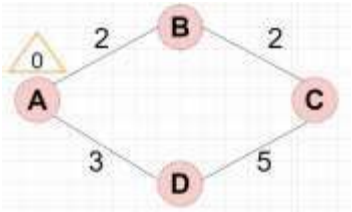

Iterasi 1				
Node	A	B	C	D
Jarak	0	∞	∞	∞
Label	U	U	U	U
Predecessor	A	-	-	-

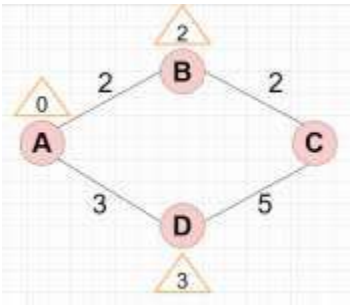

Iterasi 2				
Node	A	B	C	D
Jarak	0	2	-	3
Label	V	U	U	U
Predecessor	A	A	-	-

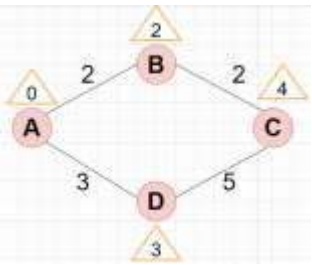

Iterasi 3				
Node	A	B	C	D
Jarak	0	2	4	3
Label	S	S	S	S
Predecessor	-	A	B	A

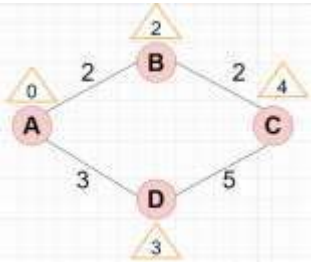

Iterasi 4				
Node	A	B	C	D
Jarak	0	2	4	3
Label	S	S	S	S
Predecessor	-	A	B	A

Kesimpulan Rute:

A ❼ B ❼ C