Which Artist has the most Albums?

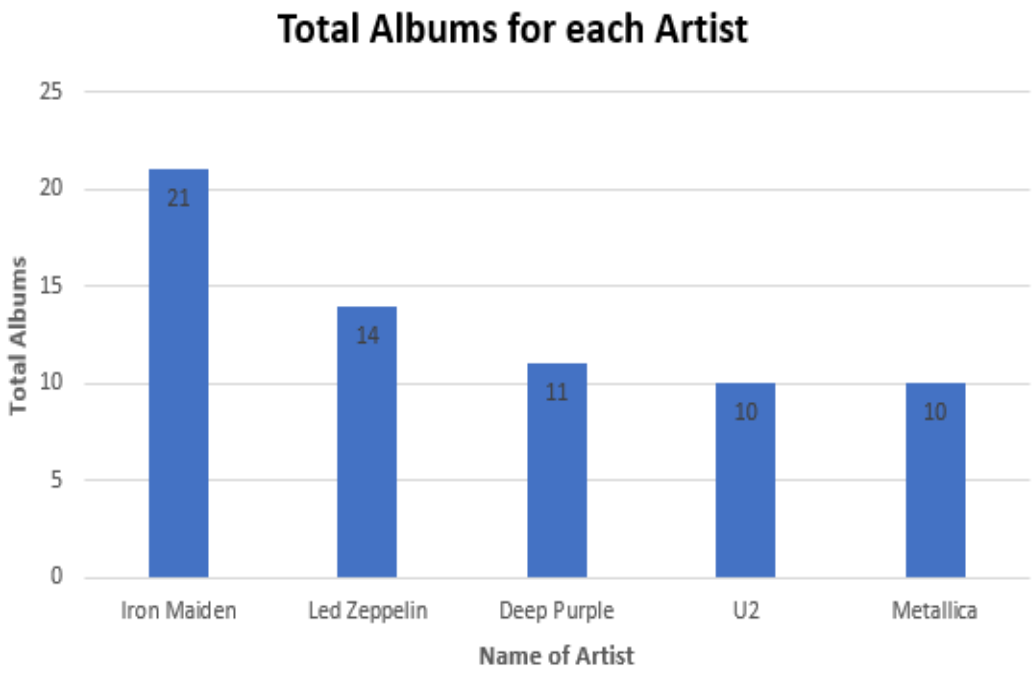

As you see in chart in X-axis represent the name of Artist and Y-axis represent the Total Album.

In this case we want to search for which artist has the most albums and the chart tell us the biggest number we have is 21 albums which refer to the name of artist which was Iron Maiden.

Jana Mohammed Aloufi

When the highest order for Daan Peeters was ordered?

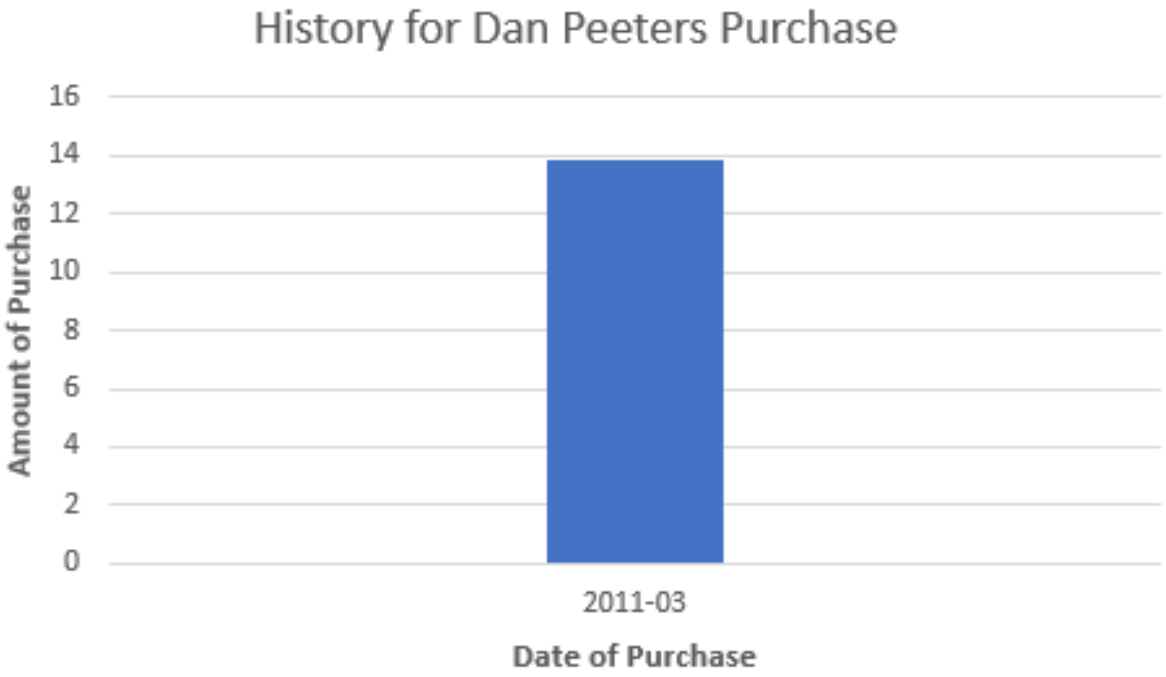

As you see in chart in X-axis represent the time that the purchase happened and Y-axis represent the total amount for each purchase.

In this case we want to search about the time that the Daan Peeters made order with highest amount in the past between 2011-01-01 and 2014-01-01 years. In the chart tell us the time for highest order's amount which was in 2011-03 with 13.86 amount.

Jana Mohammed Aloufi

Which Track name in Frank Album have the highest total Bytes?

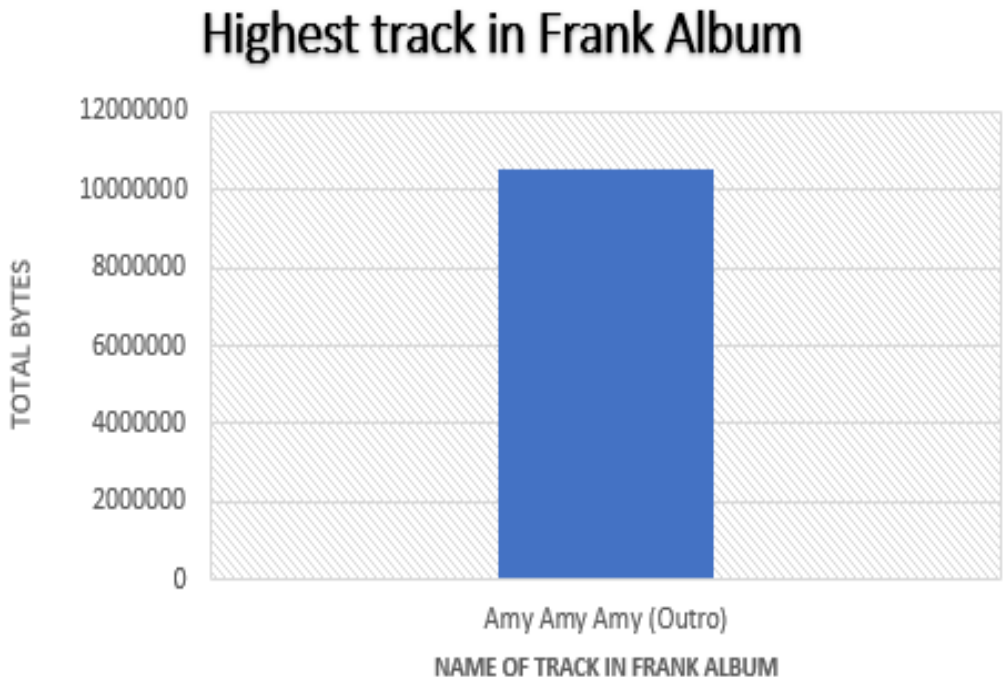

As you see in chart in X-axis represent the name of track in Frank Album and Y-axis represent the total Bytes for each name of track.

The chart represent the name of Frank Album that have the highest Bytes which are Amy Amy Amy (Outro) track with 10564704 Bytes.

Jana Mohammed Aloufi

Which Employee have the most number of customer they work with she/he?

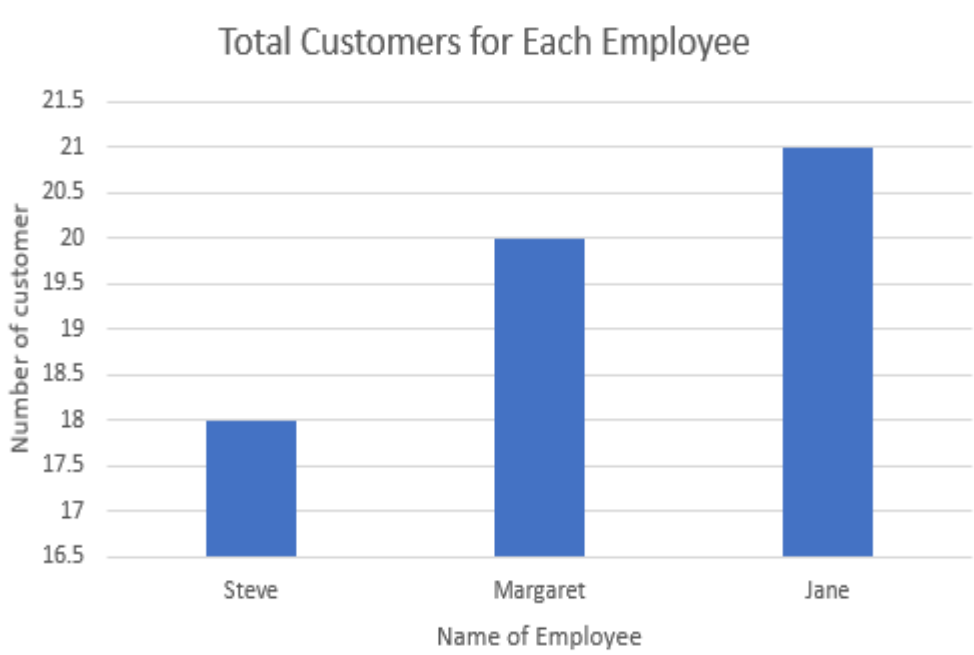

As you see in chart in X-axis represent the name of employee and Y-axis represent the number of customer.

In this case we want to search for which Employee has the most numbers of customer and the chart tell us the biggest number the employee has is 21 customers which refer to the name of Employee which was Jane Peacock.

Jana Mohammed Aloufi