Started on	Thursday, 1 June 2023, 2:48 PM
State	Finished
Completed on	Thursday, 1 June 2023, 3:03 PM
Time taken	15 mins 3 secs

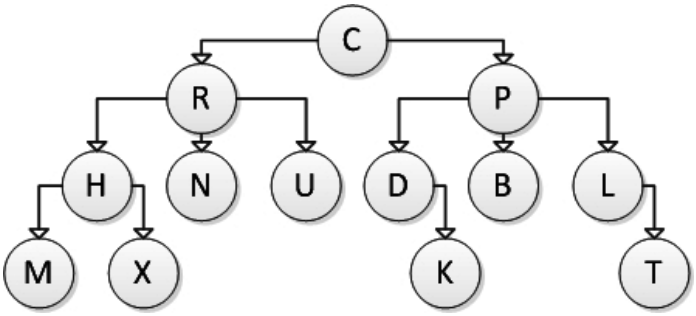

Question **1**
Correct
Mark 1.00 out of 1.00

Consider the following tree diagram:

Which of the following nodes are root nodes?

Select one:

- a. R
- b. R and P
- c. C
- d. P

Correct

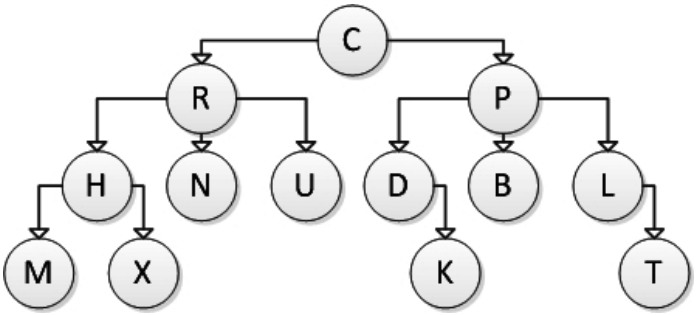

Question **2**
Incorrect
Mark 0.00 out of 1.00

Consider the following tree diagram:

Which of the following nodes are interior nodes?

Select one:

- a. B
- b. C and P
- c. C, N, and P
- d. N

Incorrect

d. N

Incorrect

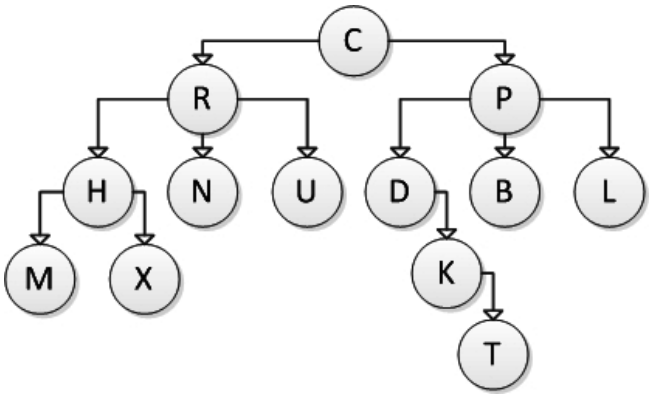

Question **3**

Incorrect

Mark 0.00 out of 1.00

Consider the following tree diagram:

What is the size of the subtree with root R?

Select one:

- a. 6
- b. 4
- c. 3
- d. 2

Incorrect

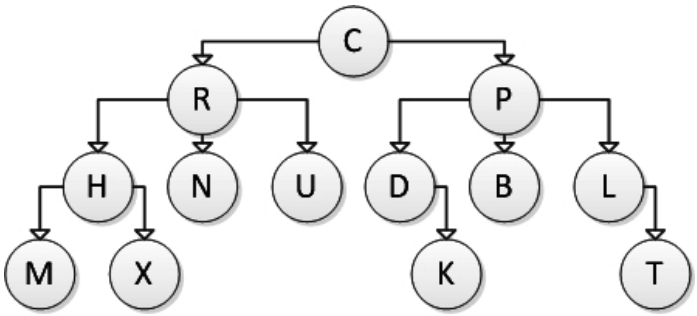

Question **4**

Correct

Mark 1.00 out of 1.00

Consider the following tree diagram:

What is the height of this tree?

Select one:

- a. 3
- b. 6
- c. 7
- d. 4

Correct

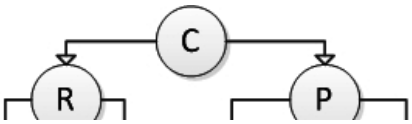

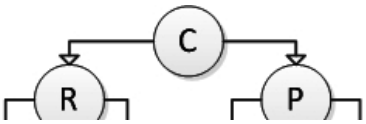

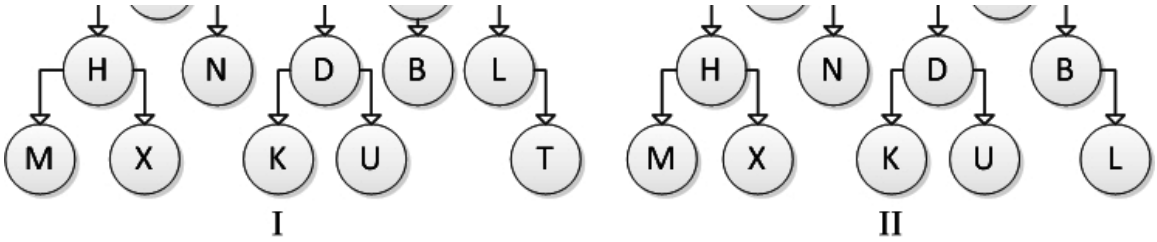

Question **5**

Correct

Mark 1.00 out of 1.00

Consider the following tree diagrams:

Which of the above are binary trees?

Select one:

- a. II only ✔ Correct
- b. Neither I nor II
- c. I only
- d. Both I and II

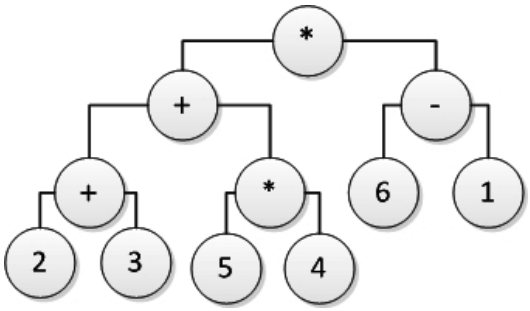

Question **6**

Correct

Mark 1.00 out of 1.00

Consider the following tree diagram:

Which arithmetic expression is represented by this tree?

Select one:

- a. 2 + 3 + 5 * 4 – 6 – 1
- b. [(2 + 3) + (5 * 4)] * (6 – 1) ✔ Correct
- c. (2 + 3) * (5 * 4) * (6 – 1)
- d. (2 + 3) + (5 * 4) * 6 * (– 1)

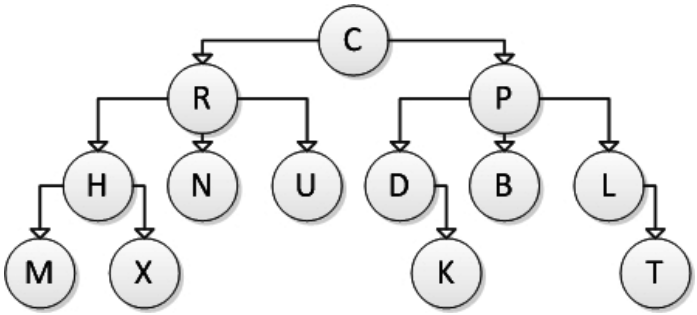

Question **7**

Incorrect

Mark 0.00 out of 1.00

Consider the following tree diagram:

Which of the following is a path in the tree?

Select one:

a. K, D, P
b. C, R, N, X
c. T, L, P, C
d. R, H, X

✖ Incorrect

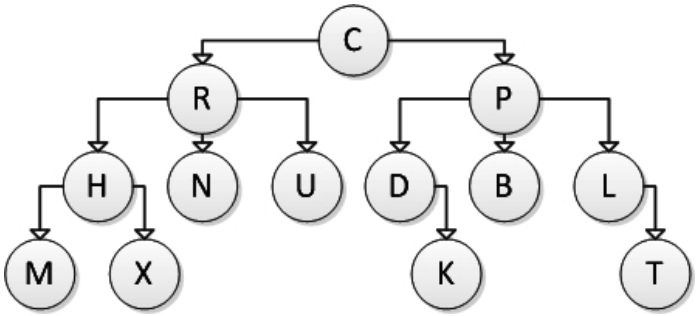

Question **8**
Correct
Mark 1.00 out of 1.00

Consider the following tree diagram:

Which of the following nodes are child nodes?

Select one:
a. C
b. C and P
c. C and X
d. P and X

✔ Correct

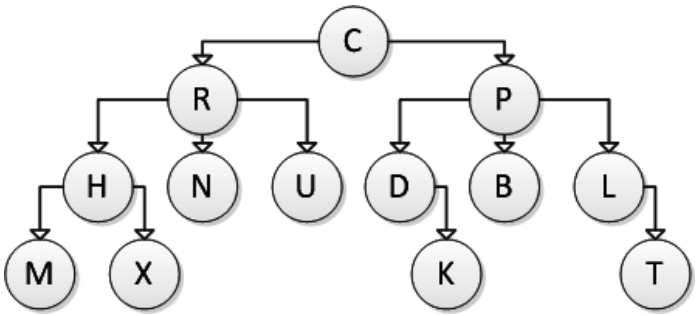

Question **9**
Correct
Mark 1.00 out of 1.00

Consider the following tree diagram:

Which of the following statements is NOT correct?

Select one:
a. Nodes H, M, and X form a subtree
b. Nodes L and T form a subtree
c. Nodes D and K form a subtree
d. Nodes R and N form a subtree

✔ Correct

Question **10**
Correct
Mark 1.00 out

Consider the following tree diagram:

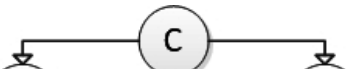

of 1.00

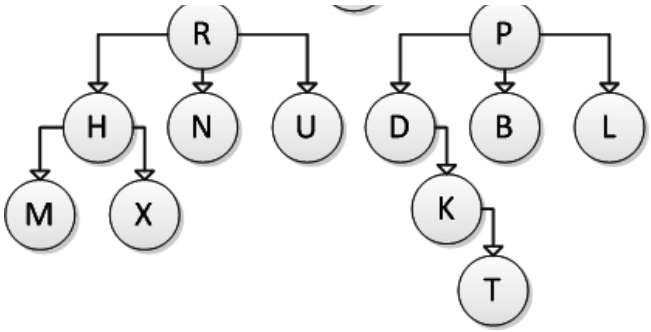

What is the size of this tree?

Select one:

- a. 5
- b. 4
- c. 6
- d. 13 ✔ Correct

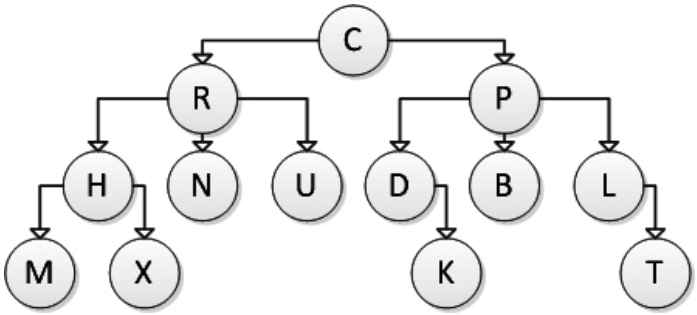

Question **11**

Correct

Mark 1.00 out of 1.00

Consider the following tree diagram:

Which of the following nodes are leaf nodes?

Select one:

- a. B ✔ Correct
- b. C
- c. B and H
- d. H

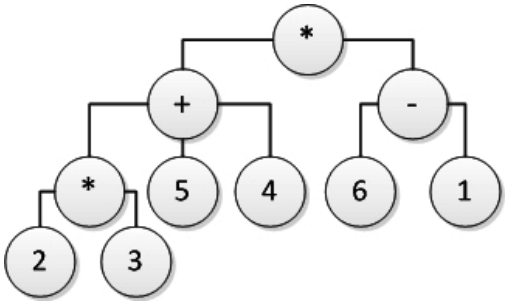

Question **12**

Correct

Mark 1.00 out of 1.00

Consider the following tree diagram:

Which arithmetic expression is represented by this tree?

Select one:

- a. 2 * 3 + 5 + 4 * 6 – 1
- b. 2 * (3 + 5 + 4) * (6 – 1)
- c. [(2 * 3) + 5 + 4] * (6 – 1) ✔ Correct
- d. 2 * 3 + 5 + 4 – 6 – 1

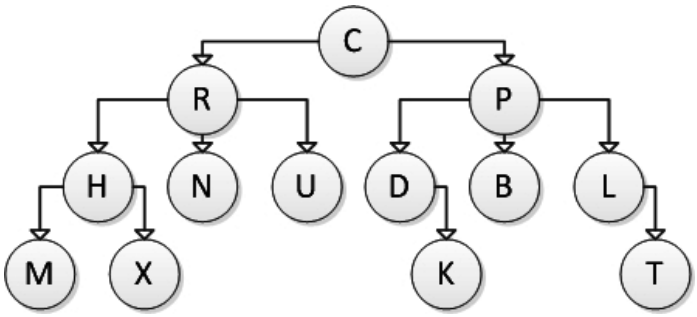

Question **13**

Correct

Mark 1.00 out of 1.00

Consider the following tree diagram:

Which of the following nodes are siblings?

Select one:

- a. D and B ✔ Correct
- b. D and U
- c. H and M
- d. L and T

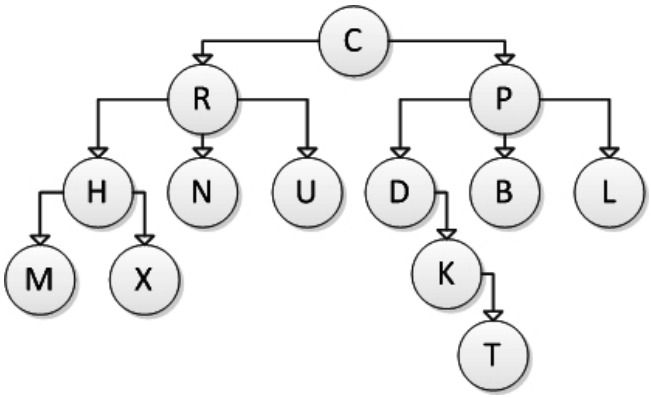

Question **14**

Correct

Mark 1.00 out of 1.00

Consider the following tree diagram:

What is the height of the subtree with root R?

Select one:

- a. 3 ✔ Correct
- b. 6
- c. 2
- d. 4

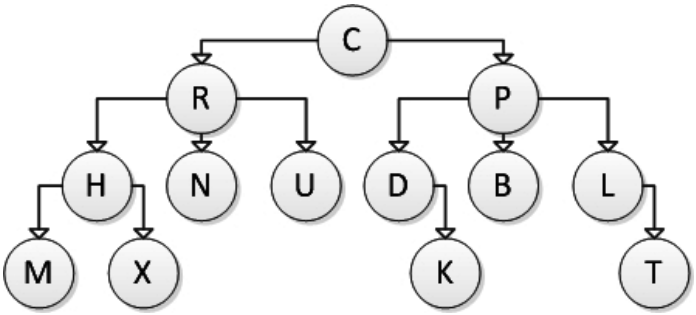

Question **15**
Correct
Mark 1.00 out of 1.00

Consider the following tree diagram:

Which of the following statements is NOT correct?

Select one:

- a. H is an ancestor of M
- b. D is an ancestor of P ✔ Correct
- c. R is an ancestor of N
- d. C is an ancestor of N

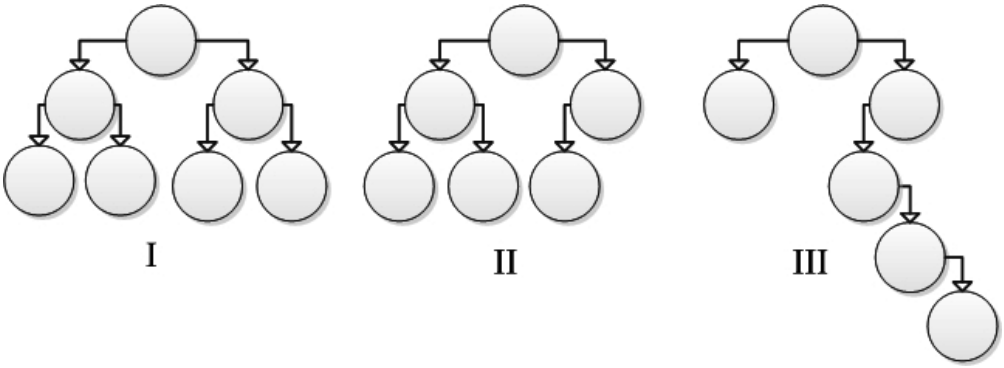

Question **16**
Correct
Mark 1.00 out of 1.00

Consider the following tree diagrams:

Which of these trees is considered to be balanced?

Select one:

- a. I and II only ✔ Correct
- b. I only
- c. II and III only
- d. I and III only

Question **17**
Correct
Mark 1.00 out of 1.00

Consider a balanced binary tree with 520 nodes. The average length of all paths from the root to the leaves is approximately ____.

Select one:

- a. 13
- b. 9 ✔ Correct
- c. 12

d. 10

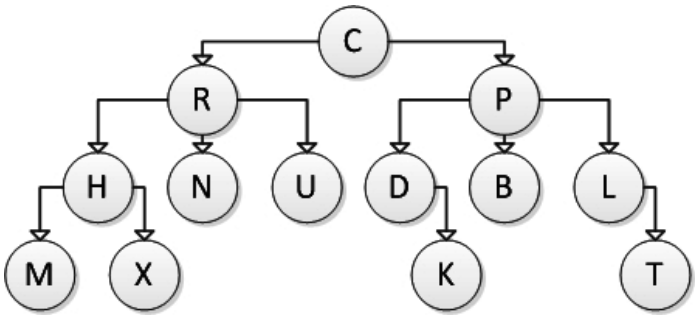

Question **18**
Correct
Mark 1.00 out of 1.00

Consider the following tree diagram:

Which of the following nodes are parent nodes?

Select one:

a. R ✔ Correct

b. N

c. M

d. B

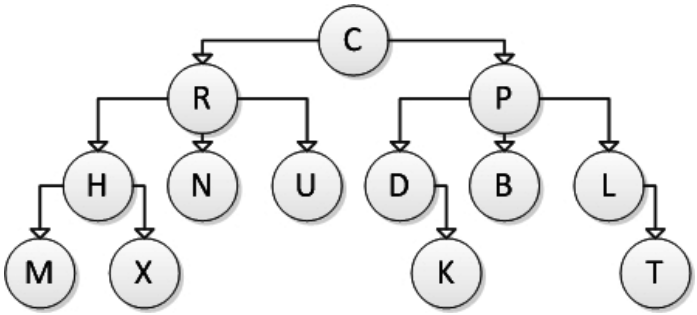

Question **19**
Incorrect
Mark 0.00 out of 1.00

Consider the following tree diagram:

Which of the following is NOT a path starting with the node P in the tree?

Select one:

a. P, B

b. P, K, D

c. P ✖ Incorrect

d. P, L, T

Question **20**
Correct
Mark 1.00 out of 1.00

A balanced binary search tree

Select one:

a. always has the same number of nodes

b. has approximately as many descendants on the right as on the left for each subtree ✔ Correct

c. takes O(1) time for insertion

c. takes O(1) time for insertion

d. must move each node down by one slot to accommodate a newly inserted node

◀ Recursive Tree Print

Jump to...

Tree Structures Quiz ▶