Jason Phan
March 31st, 2023
CS303

Assignment 4

Q1 (15 points) Draw an expression tree corresponding to each of the following:

a) Inorder traversal is: x / y + 3 * b / c
b) Postorder traversal is: x y z + a b – c * / –
c) Preorder traversal is: * + a – x y / c d

a)

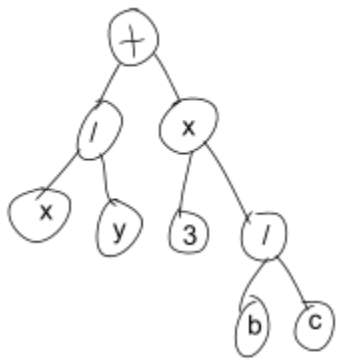

b)

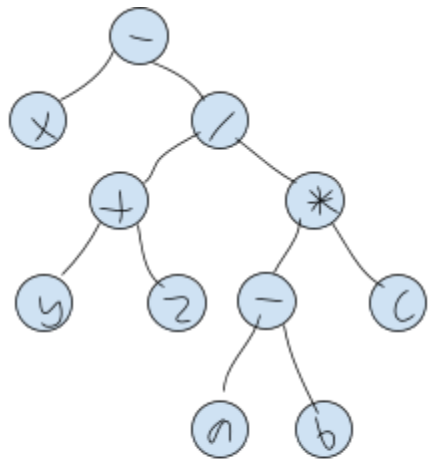

c)

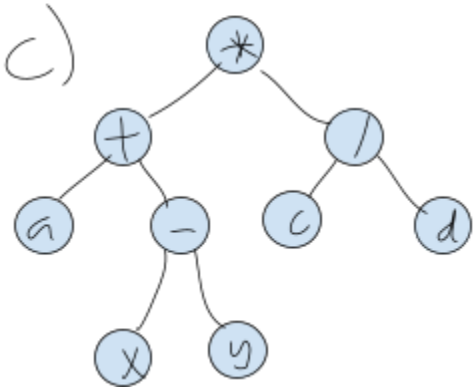

Q2 (10 points) Considered the output of a to_string method below and show the tree that would be built by the following data lines is the binary search tree.

30
15
4
NULL
NULL
20
18
NULL
19
NULL
NULL
NULL
35
32
NULL
NULL
38
NULL
NULL

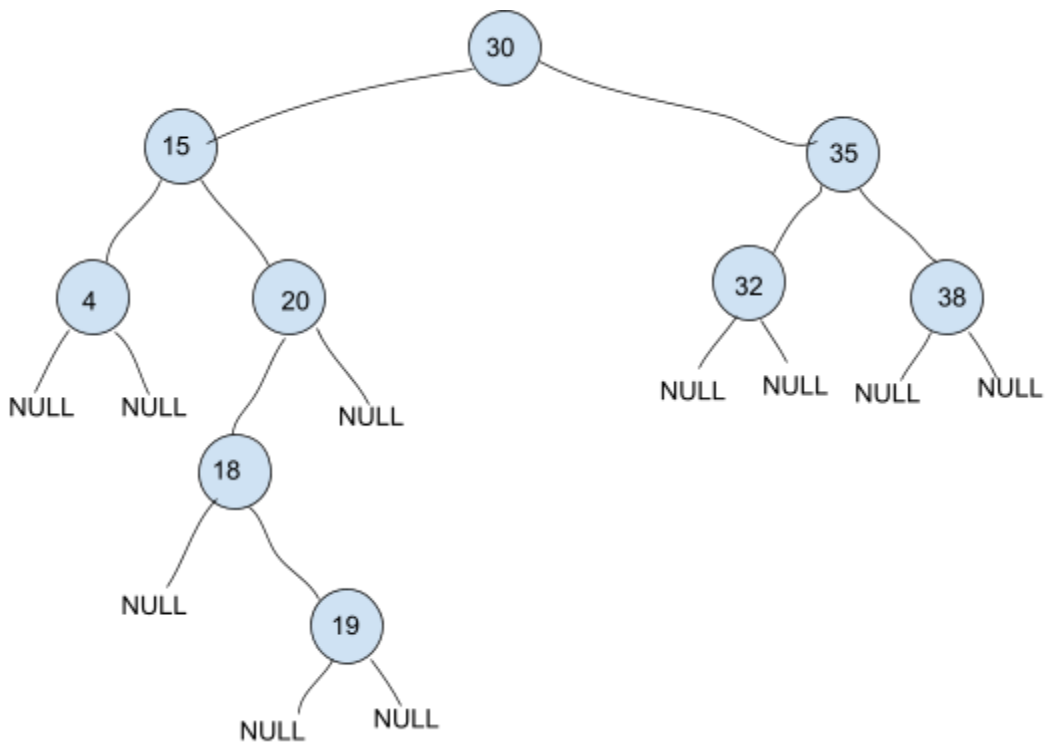