Assignment-4

1)

a)

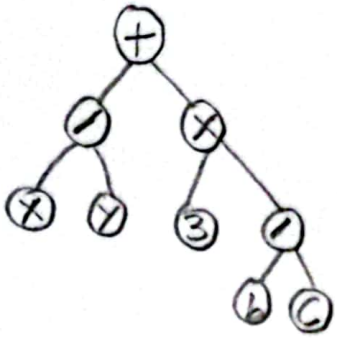

Inorder traversal is:

X / Y + 3 * b/c

b)

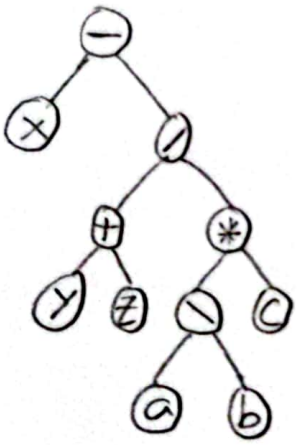

Postorder traversal is:

X Y Z + ab - c * / -

c)

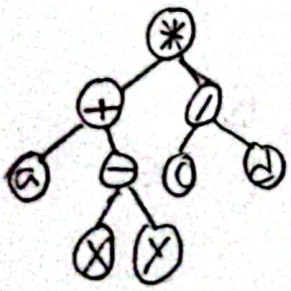

Preorder traversal is:

* + a - x y / c d

④ ~~Q2~~

Q2)

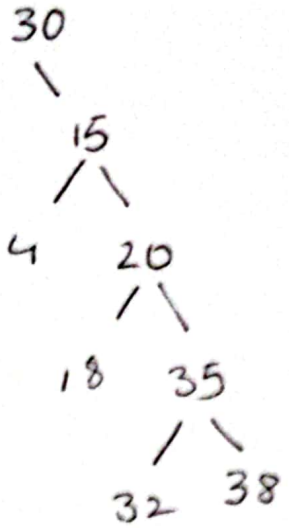

he

∴

∵

a)