Who would win this showdown?

HERO 1
vs.
HERO 2

VOTE

STATS

HERO 4	75%
HERO 7	70%
HERO 9	65%
HERO 1	60%
HERO 2	55%
HERO 6	50%
HERO 3	45%
HERO 5	40%

VOTE

STATS