[redacted] [redacted] [redacted] [redacted]

[redacted]: 5
[redacted]: [redacted]

[redacted]:
[redacted] 1: [redacted] [redacted]: 17 × 10 = ?
[redacted] 2: [redacted] [redacted]: 14 × 20 = ?
[redacted] 3: [redacted] [redacted]: 35 - 32 = ?
[redacted] 4: [redacted] [redacted]: 3 + 53 = ?
[redacted] 5: [redacted] [redacted]: 94 + 20 = ?
[redacted] 6: [redacted] [redacted]: 64 - 56 = ?
[redacted] 7: [redacted] [redacted]: 27 - 7 = ?
[redacted] 8: [redacted] [redacted]: 18 - 10 = ?
[redacted] 9: [redacted] [redacted]: 58 + 90 = ?