II. Teoría aplicada (45 %) Solucione tres de los siguientes cuatro planteamientos

1. Cree paso a paso un árbol AVL (Adelson-Velskii y Landis), utilizando las claves:
78, 53, 38, 36, 76, 35, 25, 89, 88, 45, 9, 6, 60, 77, 31

1) 78

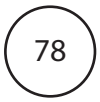

2) 53

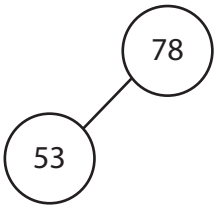

3) 38

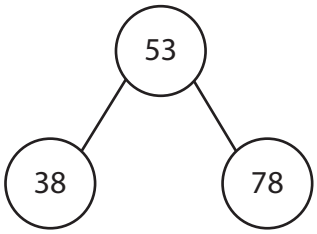

4) 36

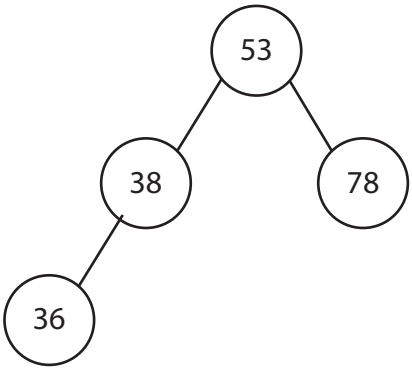

5) 76

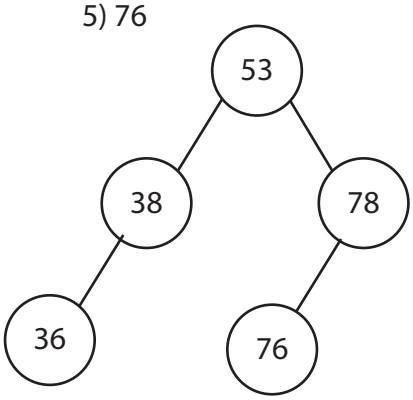

6) 35

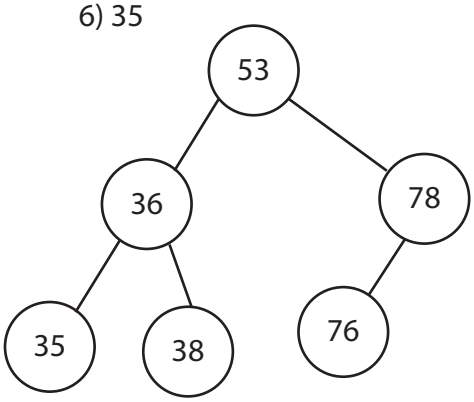

7) 25

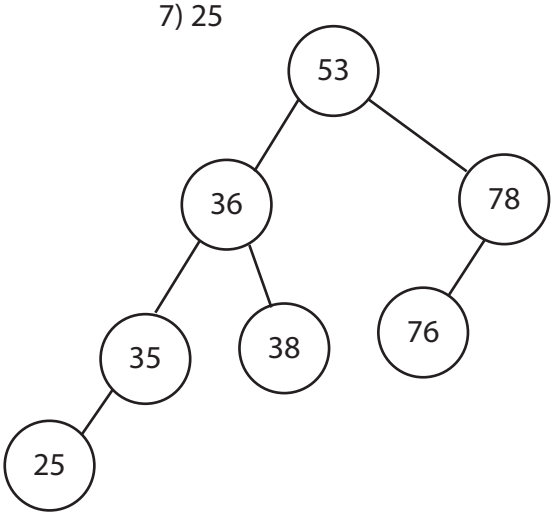

8) 89

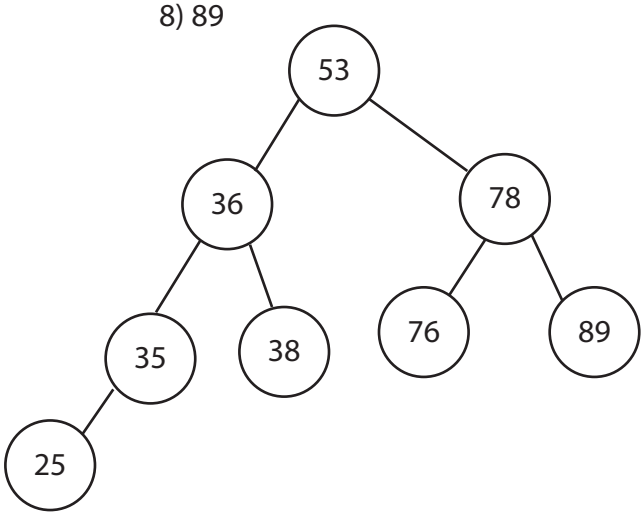

9) 88

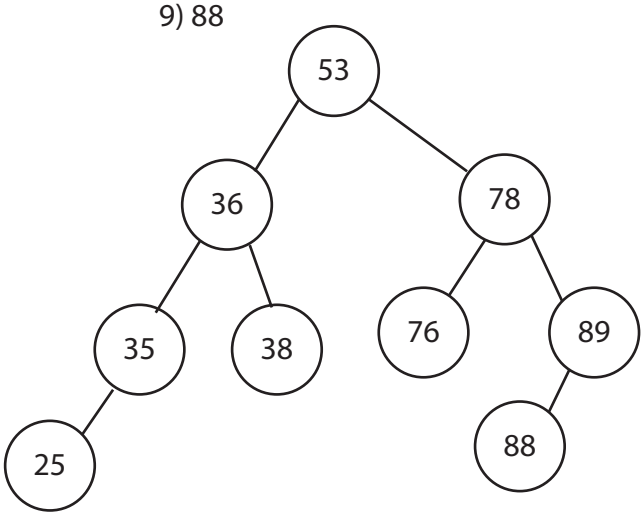

10) 45

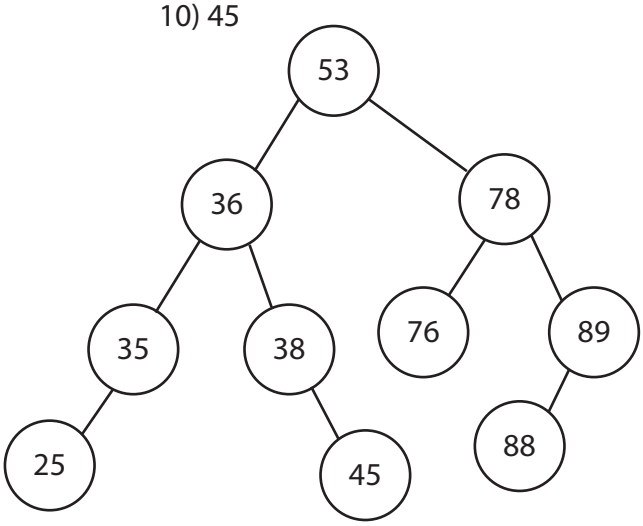

11) 9

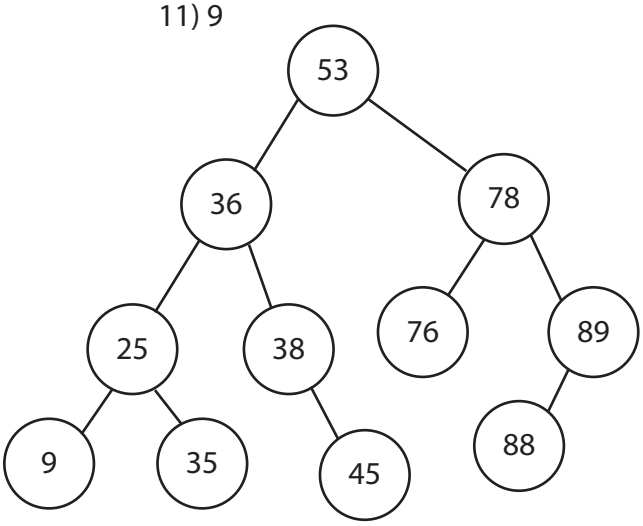

12) 6

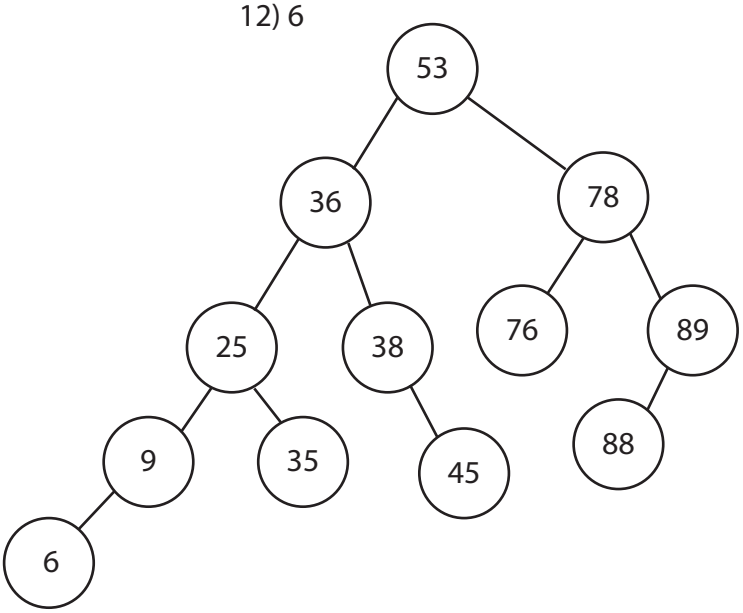

13) 60

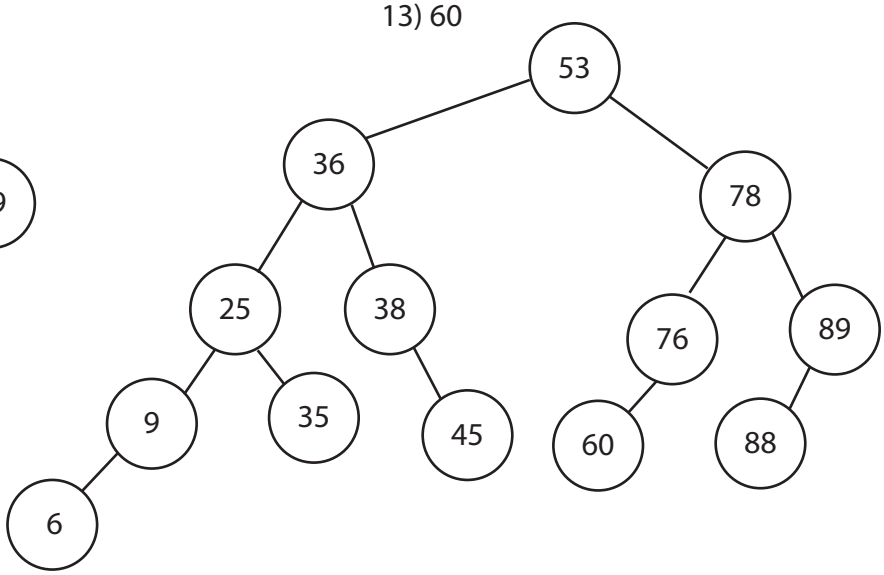

14) 77

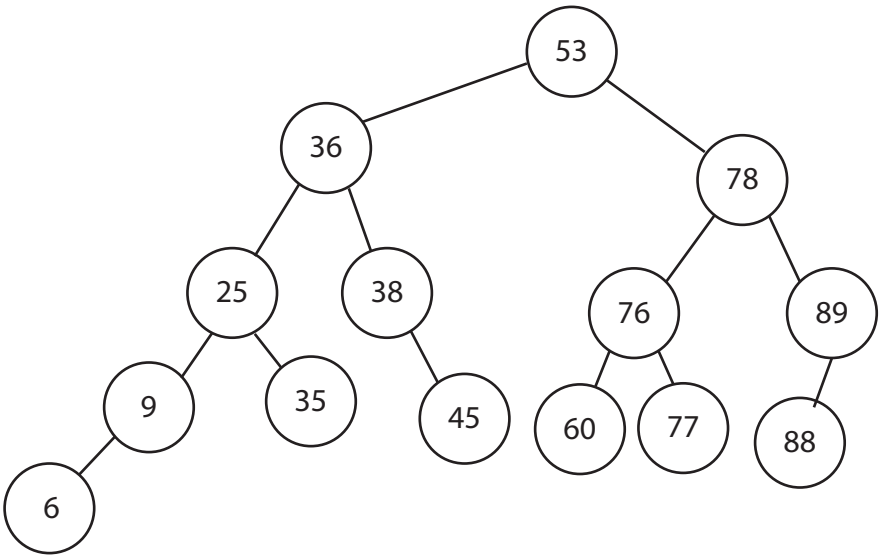
53
36
78
25
38
76
89
9
35
45
60
77
88
6

15) 31

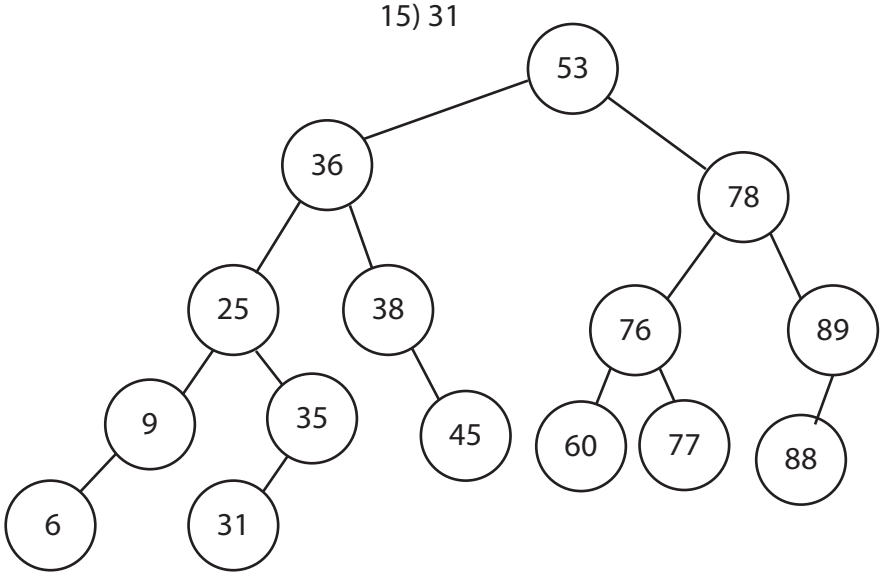
53
36
78
25
38
76
89
9
35
45
60
77
88
6
31

Cree paso a paso un árbol multicamino de búsqueda balanceado de orden tres:
51, 73, 63, 84, 59, 4, 80, 98, 53, 21, 66, 69, 32, 97, 19

1) 51

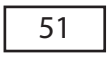

2) 73

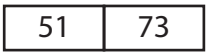

3) 63

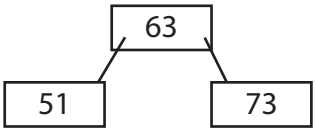

4) 84

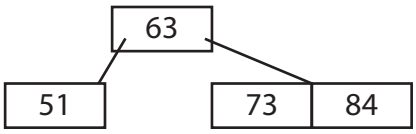

5) 59

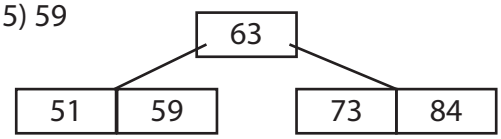

6) 4

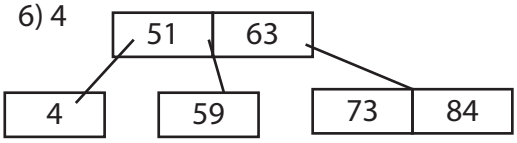

7) 80

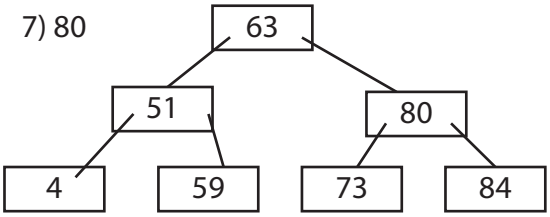

8) 98

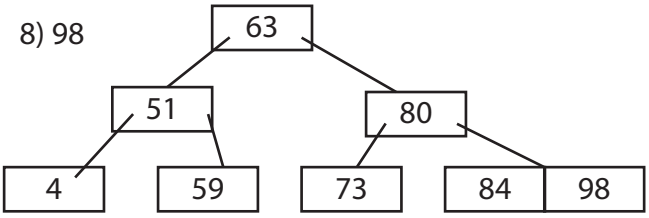

9) 53

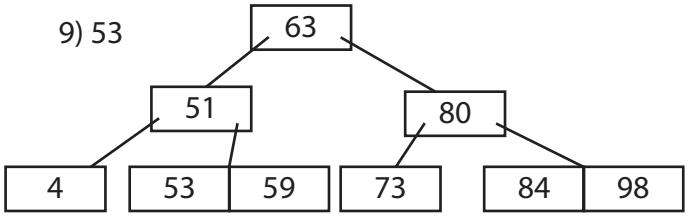

10) 21

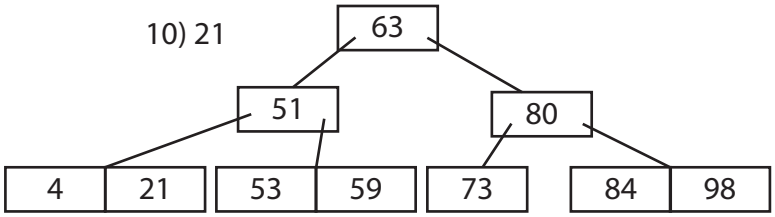

11) 66

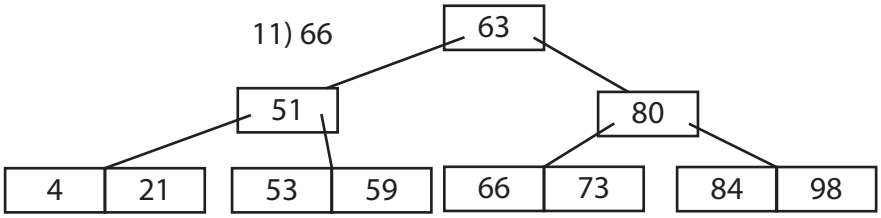

12) 69

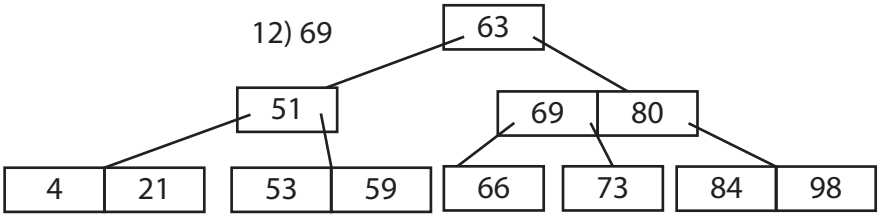

13) 32

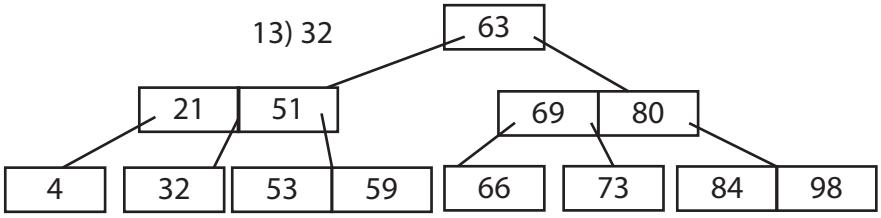

14) 97

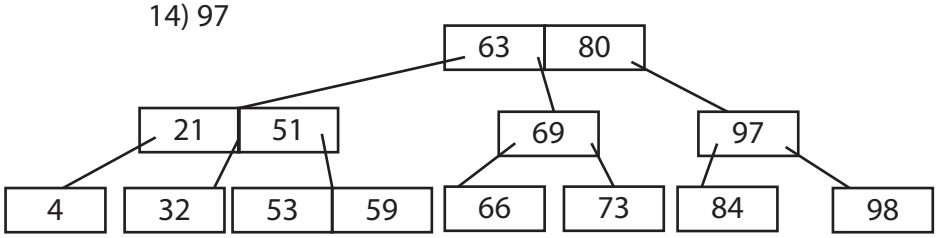

15) 19

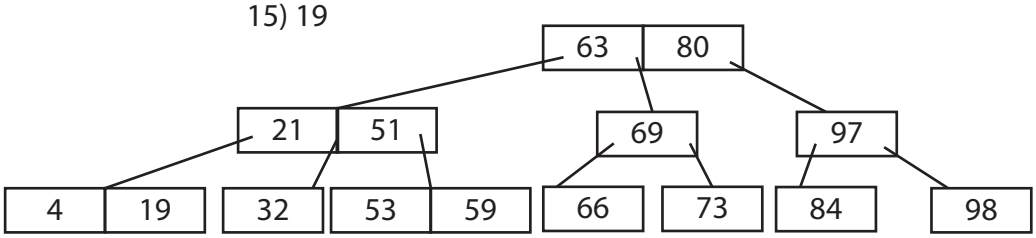

Encuentre la Matriz de adyacencia para la saga Malaz: El Libro de los Caídos

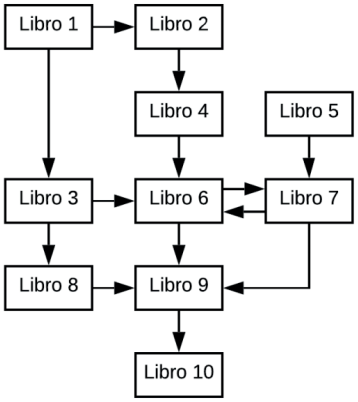

	L1	L2	L3	L4	L5	L6	L7	L8	L9	L10
L1	0	1	1	0	0	0	0	0	0	0
L2	0	0	0	1	0	0	0	0	0	0
L3	0	0	0	0	0	1	0	1	0	0
L4	0	0	0	0	0	1	0	0	0	0
L5	0	0	0	0	0	0	1	0	0	0
L6	0	0	0	0	0	0	1	0	1	0
L7	0	0	0	0	0	1	0	0	1	0
L8	0	0	0	0	0	0	0	0	1	0
L9	0	0	0	0	0	0	0	0	0	1
L10	0	0	0	0	0	0	0	0	0	0