DeepLearning.AI

# Math for Machine Learning

## Linear algebra - Week 1

Systems of linear equations

Singular and non-singular matrices

Determinants

Rank of a matrix

Row reduction

Null space

DeepLearning.AI

# System of Linear Equations

## Machine learning motivation

# Neural networks - Matrix operations

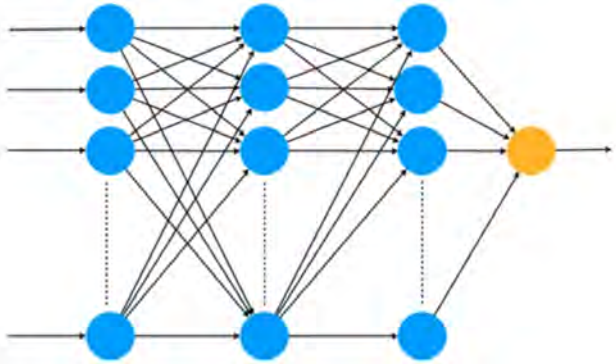

# Neural networks - Matrix operations

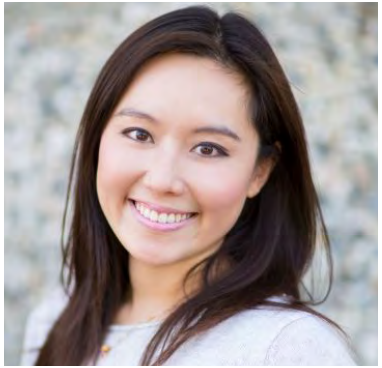

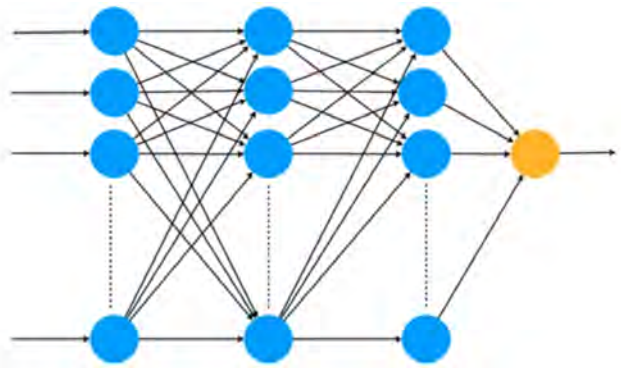

# Neural networks - Matrix operations

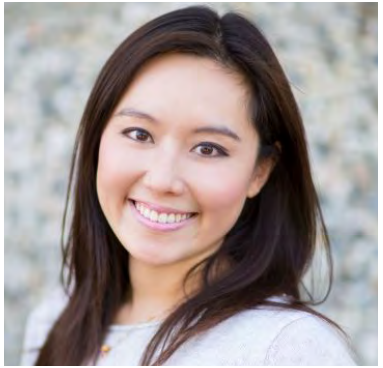

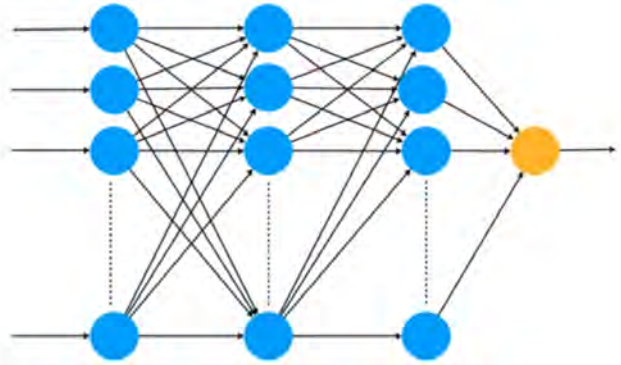

Yes, it's a face

# Neural networks - Matrix operations

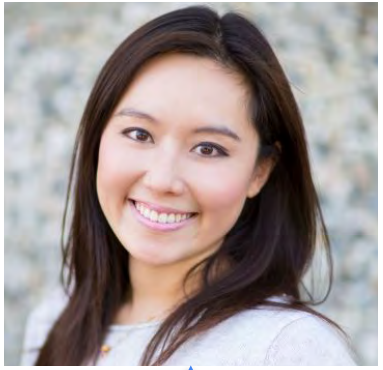

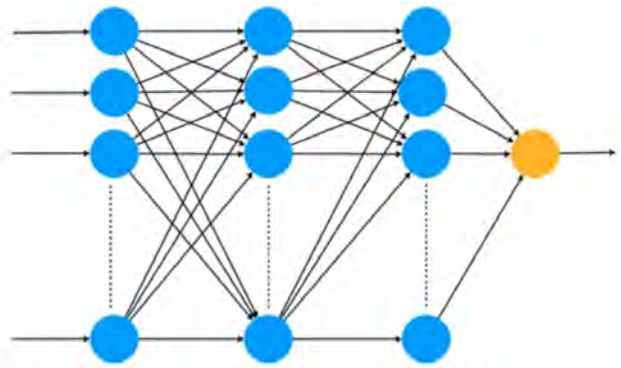

Yes, it's a face

Matrix

# Neural networks - Matrix operations

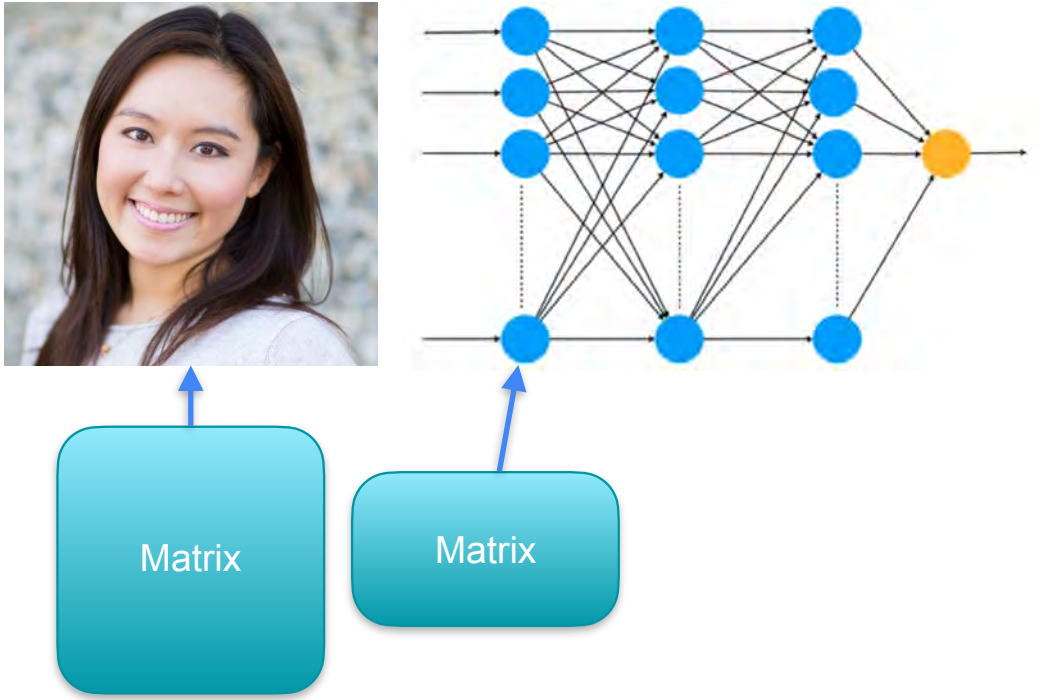


Yes, it's a face

# Neural networks - Matrix operations

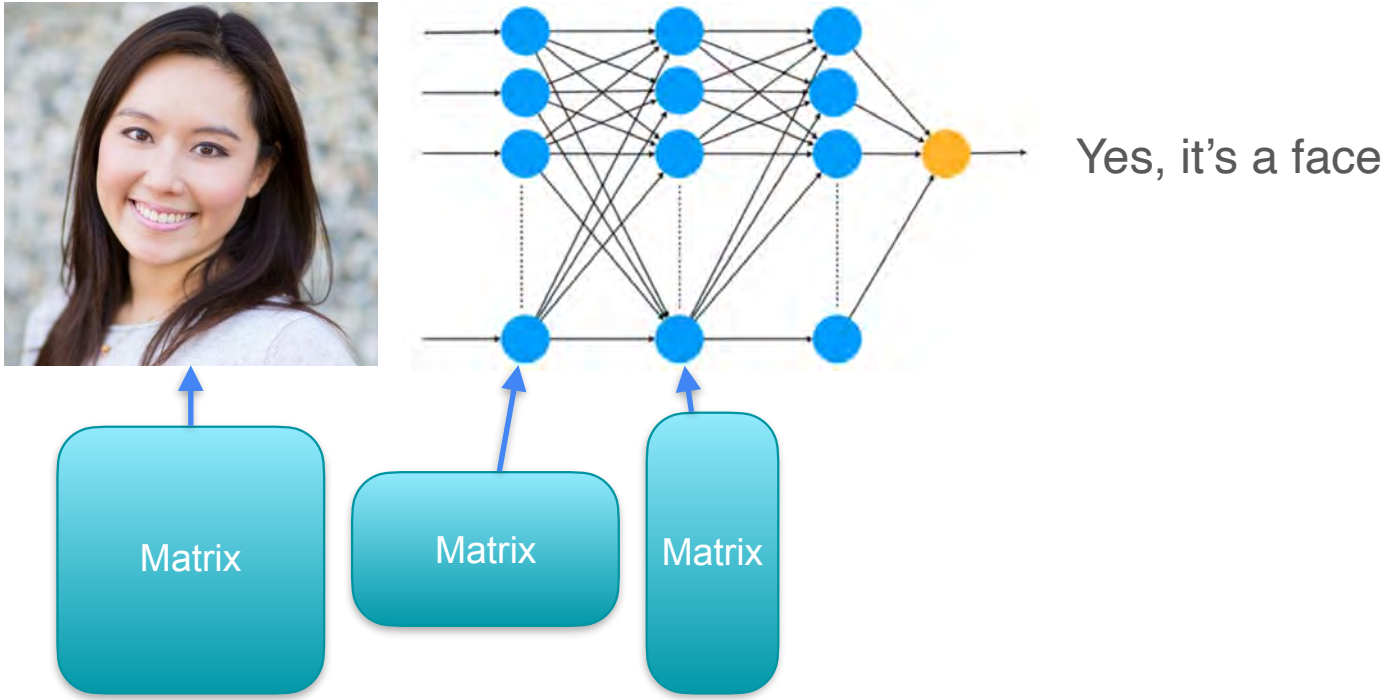

# Neural networks - Matrix operations

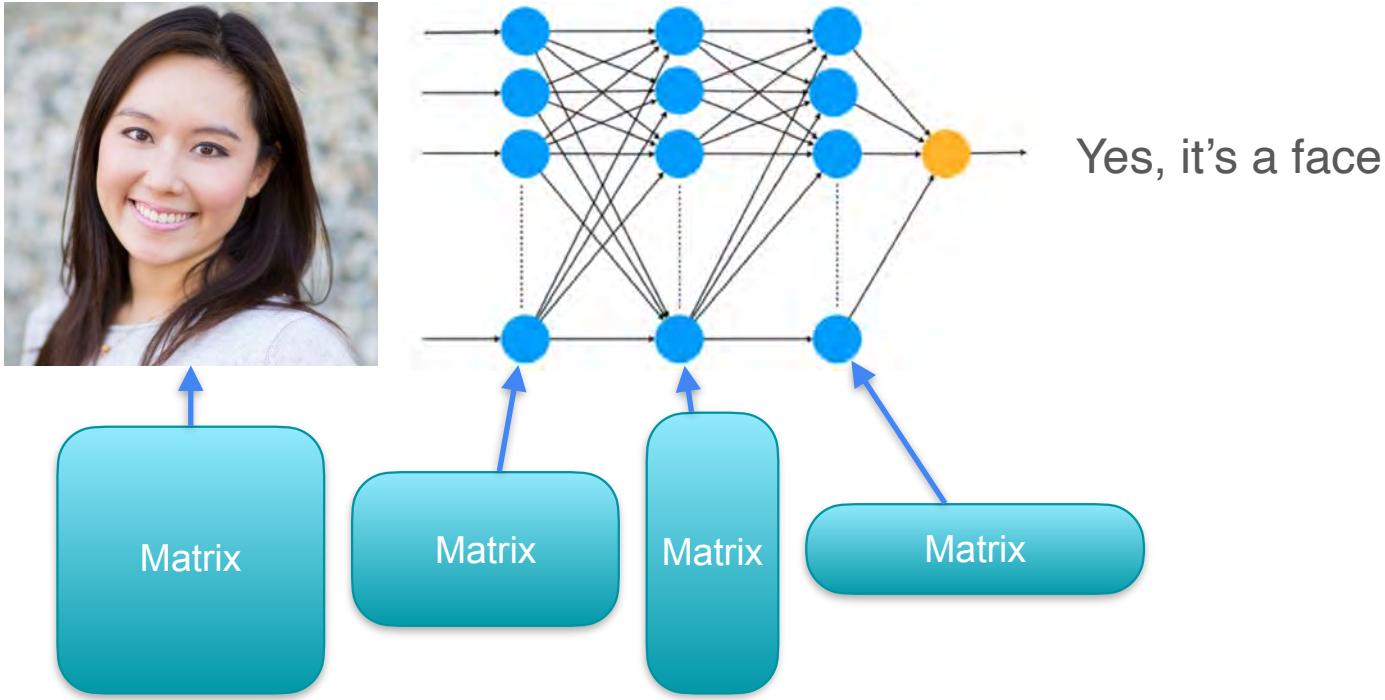

# Neural networks - image recognition

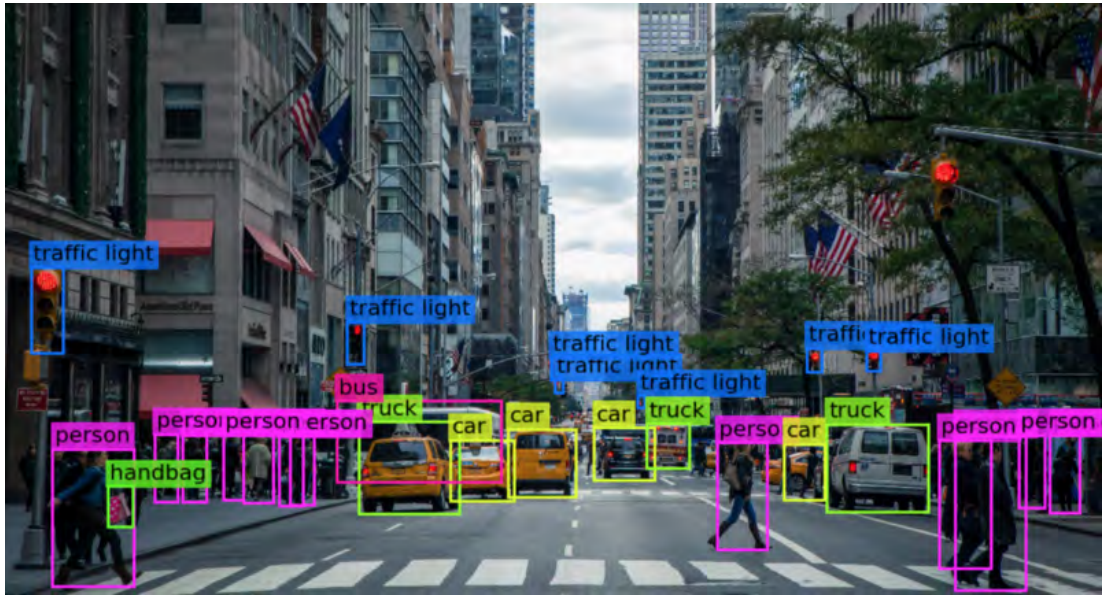


Image recognition in a busy street in New York.

- Image recognition: Getting the computer to see images and recognize what is on them.

DeepLearning.AI

# System of Linear Equations

## System of sentences

# Systems of sentences

# Systems of sentences

**System 1**

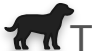
The dog is **black**

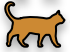
The cat is **orange**

# Systems of sentences

**System 1**

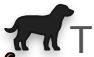
The dog is **black**

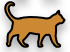
The cat is **orange**

**System 2**

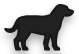
The dog is **black**

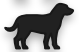
The dog is **black**

# Systems of sentences

**System 1**

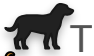
The dog is **black**

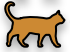
The cat is **orange**

**System 2**

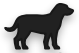
The dog is **black**

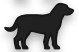
The dog is **black**

**System 3**

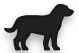
The dog is **black**

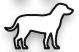
The dog is **white**

# Systems of sentences

**System 1**

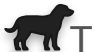
The dog is **black**

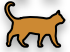
The cat is **orange**

**System 2**

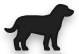
The dog is **black**

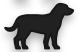
The dog is **black**

**System 3**

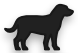
The dog is **black**

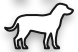
The dog is **white**

Complete

# Systems of sentences

**System 1**

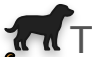
The dog is **black**

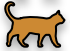
The cat is **orange**

Complete

**System 2**

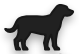
The dog is **black**

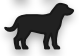
The dog is **black**

Redundant

**System 3**

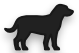
The dog is **black**

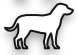
The dog is **white**

# Systems of sentences

**System 1**

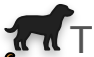
The dog is **black**

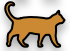
The cat is **orange**

Complete

**System 2**

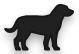
The dog is **black**

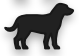
The dog is **black**

Redundant

**System 3**

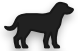
The dog is **black**

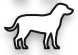
The dog is **white**

Contradictory

# Systems of sentences

**System 1**

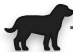
The dog is **black**

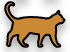
The cat is **orange**

Complete

**System 2**

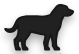
The dog is **black**

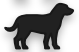
The dog is **black**

Redundant

**Singular**

**System 3**

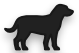
The dog is **black**

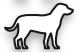
The dog is **white**

Contradictory

**Singular**

# Systems of sentences

**System 1**

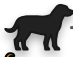
The dog is **black**

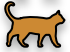
The cat is **orange**

Complete

**Non-singular**

**System 2**

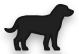
The dog is **black**

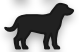
The dog is **black**

Redundant

**Singular**

**System 3**

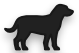
The dog is **black**

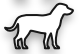
The dog is **white**

Contradictory

**Singular**

# Systems of sentences

**System 1**

The dog is **black**
The cat is **orange**
The bird is **red**

**System 2**

The dog is **black**
The dog is **black**
The bird is **red**

**System 3**

The dog is **black**
The dog is **black**
The dog is **black**

**System 4**

The dog is **black**
The dog is **white**
The bird is **red**

# Systems of sentences

**System 1**

The dog is **black**
The cat is **orange**
The bird is **red**

Complete

**Non-singular**

**System 2**

The dog is **black**
The dog is **black**
The bird is **red**

**System 3**

The dog is **black**
The dog is **black**
The dog is **black**

**System 4**

The dog is **black**
The dog is **white**
The bird is **red**

# Systems of sentences

**System 1**

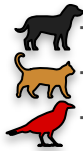

The dog is **black**
The cat is **orange**
The bird is **red**

Complete

**Non-singular**

**System 2**

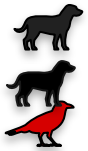

The dog is **black**
The dog is **black**
The bird is **red**

Redundant

**Singular**

**System 3**

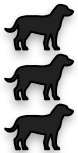

The dog is **black**
The dog is **black**
The dog is **black**

**System 4**

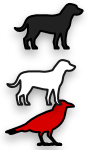

The dog is **black**
The dog is **white**
The bird is **red**

# Systems of sentences

**System 1**

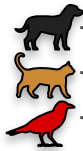

The dog is **black**
The cat is **orange**
The bird is **red**

Complete

**Non-singular**

**System 2**

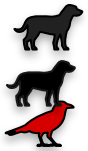

The dog is **black**
The dog is **black**
The bird is **red**

Redundant

**Singular**

**System 3**

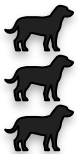

The dog is **black**
The dog is **black**
The dog is **black**

Redundant

**Singular**

**System 4**

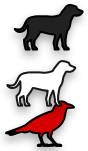

The dog is **black**
The dog is **white**
The bird is **red**

# Systems of sentences

| System 1 | System 2 | System 3 | System 4 |
|---|---|---|---|
| The dog is **black** | The dog is **black** | The dog is **black** | The dog is **black** |
| The cat is **orange** | The dog is **black** | The dog is **black** | The dog is **white** |
| The bird is **red** | The bird is **red** | The dog is **black** | The bird is **red** |
| Complete | Redundant | Redundant | Contradictory |
| **Non-singular** | **Singular** | **Singular** | **Singular** |

# Quiz: Systems of sentences

Given this system:

- Between the dog, the cat, and the bird, one is red.
- Between the dog and the cat, one is orange.
- The dog is black.

**Problem 1:**

What color is the bird?

**Problem 2:**

Is this system singular or non-singular?

# Solution: Systems of information

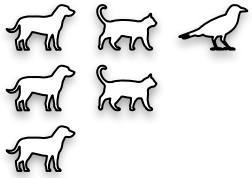

Given this system:

- Between the dog, the cat, and the bird, one is red.
- Between the dog and the cat, one is orange.
- The dog is black.

# Solution: Systems of information

Given this system:

- Between the dog, the cat, and the bird, one is red.
- Between the dog and the cat, one is orange.
- The dog is black.

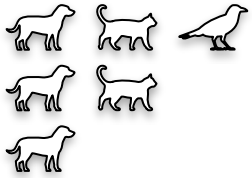

**Solution 1:**

# Solution: Systems of information

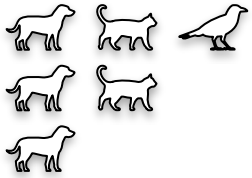

Given this system:

- Between the dog, the cat, and the bird, one is red.
- Between the dog and the cat, one is orange.
- The dog is black.

**Solution 1:**

The bird is red. 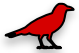

# Solution: Systems of information

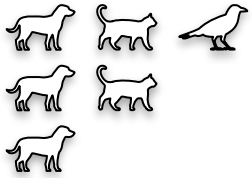

Given this system:

- Between the dog, the cat, and the bird, one is red.
- Between the dog and the cat, one is orange.
- The dog is black.

**Solution 1:**

The bird is red. 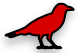

# Solution: Systems of information

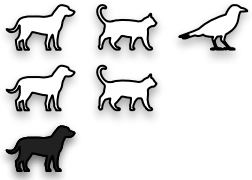

Given this system:

- Between the dog, the cat, and the bird, one is red.
- Between the dog and the cat, one is orange.
- The dog is black.

**Solution 1:**

The bird is red. 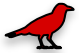

# Solution: Systems of information

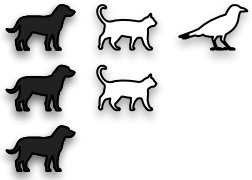

Given this system:

- Between the dog, the cat, and the bird, one is red.
- Between the dog and the cat, one is orange.
- The dog is black.

**Solution 1:**

The bird is red. 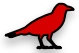

# Solution: Systems of information

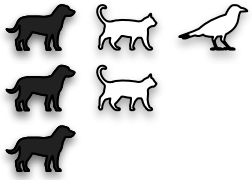

Given this system:

- Between the dog, the cat, and the bird, one is red.
- Between the dog and the cat, one is orange.
- The dog is black.

**Solution 1:**

The bird is red. 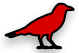

# Solution: Systems of information

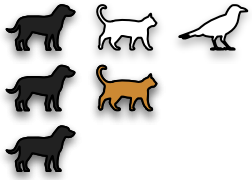

Given this system:

- Between the dog, the cat, and the bird, one is red.
- Between the dog and the cat, one is orange.
- The dog is black.

**Solution 1:**

The bird is red. 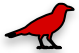

# Solution: Systems of information

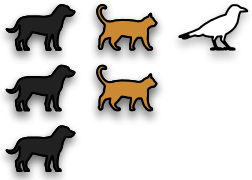

Given this system:

- Between the dog, the cat, and the bird, one is red.
- Between the dog and the cat, one is orange.
- The dog is black.

**Solution 1:**

The bird is red. 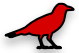

# Solution: Systems of information

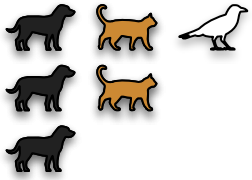

Given this system:

- Between the dog, the cat, and the bird, one is red.
- Between the dog and the cat, one is orange.
- The dog is black.

**Solution 1:**

The bird is red. 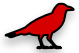

# Solution: Systems of information

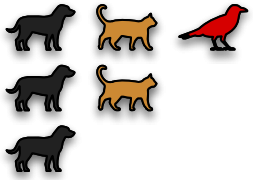

Given this system:

- Between the dog, the cat, and the bird, one is red.
- Between the dog and the cat, one is orange.
- The dog is black.

**Solution 1:**

The bird is red. 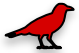

# Solution: Systems of information

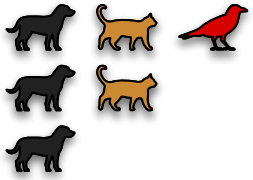

Given this system:

- Between the dog, the cat, and the bird, one is red.
- Between the dog and the cat, one is orange.
- The dog is black.

**Solution 1:**

The bird is red. 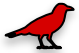

**Solution 2:**

It is non-singular. 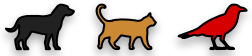

DeepLearning.AI

# System of Linear Equations

## System of equations

# Sentences → Equations

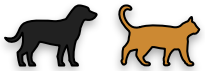

**Sentences**

Between the dog and the cat, one is black.

# Sentences → Equations

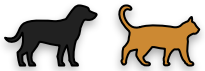

**Sentences**

Between the dog and the cat, one is black.

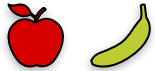

**Sentences with numbers**

The price of an apple and a banana is $10.

# Sentences → Equations

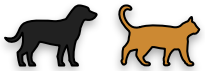

**Sentences**

Between the dog and the cat, one is black.

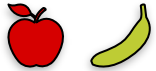

**Sentences with numbers**

The price of an apple and a banana is $10.

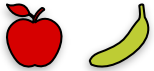

**Equations**

$a + b = 10$

# Quiz: Systems of equations 1

You go two days in a row and collect this information:

- **Day 1:** You bought an apple and a banana and they cost $10.
- **Day 2:** You bought an apple and two bananas and they cost $12.

**Question:** How much does each fruit cost?

# Solution: Systems of equations 1

- **Day 1:** You bought an apple and a banana and they cost $10.

- **Day 2:** You bought an apple and two bananas and they cost $12.

- **Solution:** An apple costs $8, a banana costs $2.

# Solution: Systems of equations 1

- **Day 1:** You bought an apple and a banana and they cost $10.

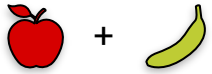 +  = $10

- **Day 2:** You bought an apple and two bananas and they cost $12.

- **Solution:** An apple costs $8, a banana costs $2.

# Solution: Systems of equations 1

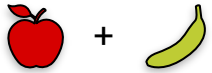

- **Day 1:** You bought an apple and a banana and they cost $10.

+ = $10

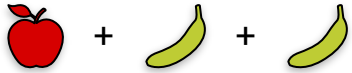

- **Day 2:** You bought an apple and two bananas and they cost $12.

+ + = $12

- **Solution:** An apple costs $8, a banana costs $2.

# Solution: Systems of equations 1

- **Day 1:** You bought an apple and a banana and they cost $10.

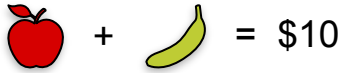


- **Day 2:** You bought an apple and two bananas and they cost $12.

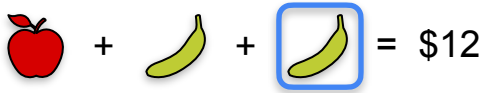


- **Solution:** An apple costs $8, a banana costs $2.

# Solution: Systems of equations 1

- **Day 1:** You bought an apple and a banana and they cost $10.

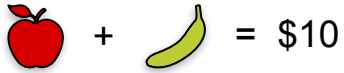


- **Day 2:** You bought an apple and two bananas and they cost $12.

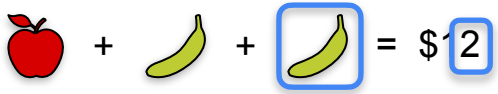


- **Solution:** An apple costs $8, a banana costs $2.

# Solution: Systems of equations 1

- **Day 1:** You bought an apple and a banana and they cost $10.

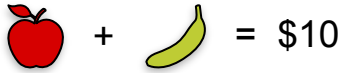


- **Day 2:** You bought an apple and two bananas and they cost $12.

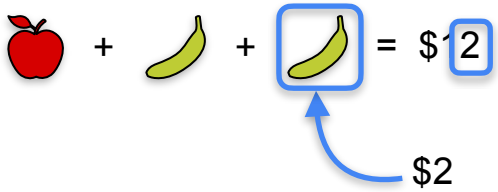


- **Solution:** An apple costs $8, a banana costs $2.

# Solution: Systems of equations 1

- **Day 1:** You bought an apple and a banana and they cost $10.

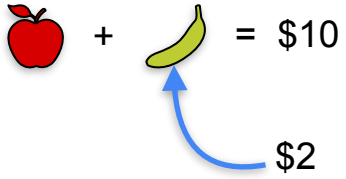


- **Day 2:** You bought an apple and two bananas and they cost $12.

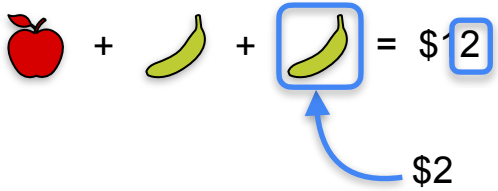


- **Solution:** An apple costs $8, a banana costs $2.

# Solution: Systems of equations 1

- **Day 1:** You bought an apple and a banana and they cost $10.

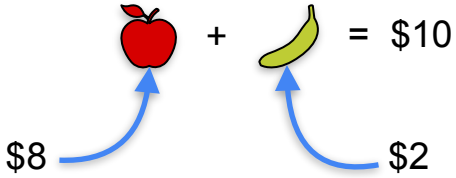


- **Day 2:** You bought an apple and two bananas and they cost $12.

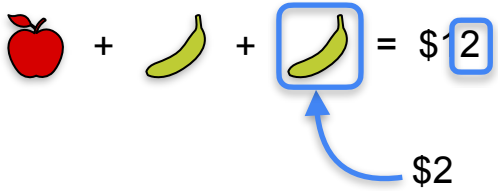


- **Solution:** An apple costs $8, a banana costs $2.

# Quiz: Systems of equations 2

You go two days in a row and collect this information:

- **Day 1:** You bought an apple and a banana and they cost $10.
- **Day 2:** You bought two apples and two bananas and they cost $20.

**Question:** How much does each fruit cost?

# Solution: Systems of equations 2

- **Day 1:** You bought an apple and a banana and they cost $10.

- **Day 2:** You bought two apples and two bananas and they cost $20.

# Solution: Systems of equations 2

- **Day 1:** You bought an apple and a banana and they cost $10.

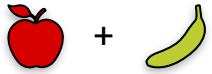 +  = $10

- **Day 2:** You bought two apples and two bananas and they cost $20.

# Solution: Systems of equations 2

- **Day 1:** You bought an apple and a banana and they cost $10.

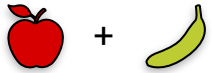

+ = $10

- **Day 2:** You bought two apples and two bananas and they cost $20.

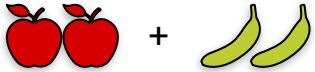

+ = $20

# Solution: Systems of equations 2

- **Day 1:** You bought an apple and a banana and they cost $10.

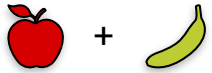

+ = $10

- **Day 2:** You bought two apples and two bananas and they cost $20.

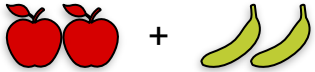

+ = $20

**Same thing!!!**

# Solution: Systems of equations 2

- **Day 1:** You bought an apple and a banana and they cost $10.

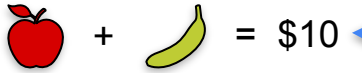


- **Day 2:** You bought two apples and two bananas and they cost $20.

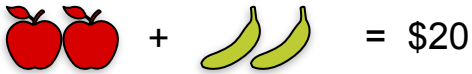


**Same thing!!!**

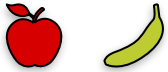

8 2

# Solution: Systems of equations 2

- **Day 1:** You bought an apple and a banana and they cost $10.

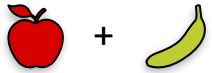 +  = $10

- **Day 2:** You bought two apples and two bananas and they cost $20.

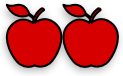 + 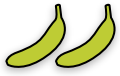 = $20

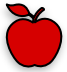

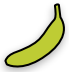

Same thing!!!

8 2

5 5

# Solution: Systems of equations 2

- **Day 1:** You bought an apple and a banana and they cost $10.

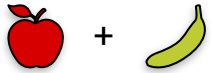 +  = $10

- **Day 2:** You bought two apples and two bananas and they cost $20.

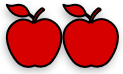 + 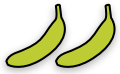 = $20

Same thing!!!

| 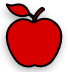 | 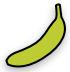 |
|---|---|
| 8 | 2 |
| 5 | 5 |
| 8.3 | 1.7 |

# Solution: Systems of equations 2

- **Day 1:** You bought an apple and a banana and they cost $10.

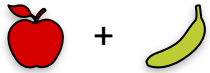 +  = $10

- **Day 2:** You bought two apples and two bananas and they cost $20.

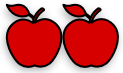 + 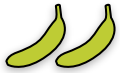 = $20

Same thing!!!

| 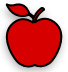 | 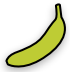 |
|---|---|
| 8 | 2 |
| 5 | 5 |
| 8.3 | 1.7 |
| 0 | 10 |

# Solution: Systems of equations 2

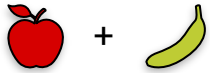

- **Day 1:** You bought an apple and a banana and they cost $10.

+ = $10

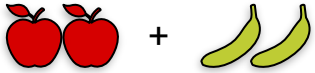

- **Day 2:** You bought two apples and two bananas and they cost $20.

+ = $20

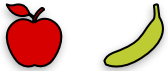

**Same thing!!!**

| | |
|---|---|
| 8 | 2 |
| 5 | 5 |
| 8.3 | 1.7 |
| 0 | 10 |

**Infinitely many solutions!**

# Quiz: Systems of equations 3

You go two days in a row and collect this information:

- **Day 1:** You bought an apple and a banana and they cost $10.
- **Day 2:** You bought two apples and two bananas and they cost $24.

**Question:** How much does each fruit cost?

# Solution: Systems of equations 3

- **Day 1:** You bought an apple and a banana and they cost $10.

- **Day 2:** You bought two apples and two bananas and they cost $24.

# Solution: Systems of equations 3

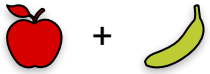

- **Day 1:** You bought an apple and a banana and they cost $10.

+ = $10

- **Day 2:** You bought two apples and two bananas and they cost $24.

# Solution: Systems of equations 3

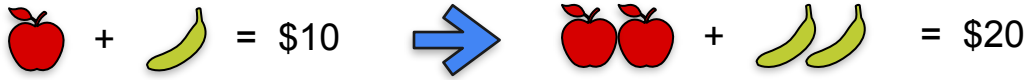

- **Day 1:** You bought an apple and a banana and they cost $10.

- **Day 2:** You bought two apples and two bananas and they cost $24.

# Solution: Systems of equations 3

- **Day 1:** You bought an apple and a banana and they cost $10.

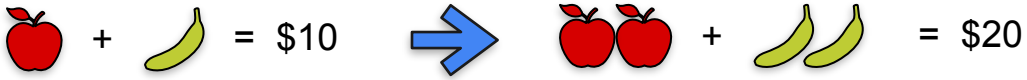


- **Day 2:** You bought two apples and two bananas and they cost $24.

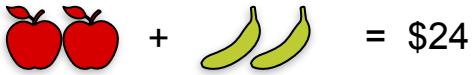

# Solution: Systems of equations 3

- **Day 1:** You bought an apple and a banana and they cost $10.

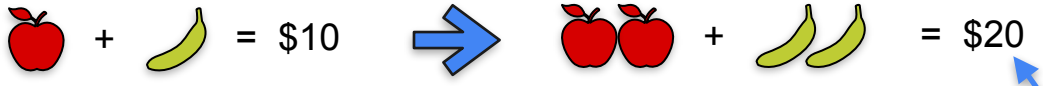


- **Day 2:** You bought two apples and two bananas and they cost $24.

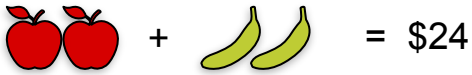


**Contradiction!**

# Solution: Systems of equations 3

- **Day 1:** You bought an apple and a banana and they cost $10.

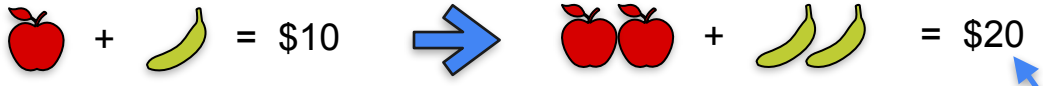


- **Day 2:** You bought two apples and two bananas and they cost $24.

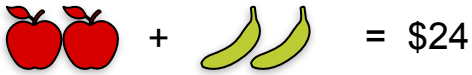


**Contradiction!**

**No solutions!**

# Systems of equations

# Systems of equations

**System 1**

- $a + b = 10$
- $a + 2b = 12$

# Systems of equations

**System 1**

- $a + b = 10$
- $a + 2b = 12$

**System 2**

- $a + b = 10$
- $2a + 2b = 20$

# Systems of equations

**System 1**

- $a + b = 10$
- $a + 2b = 12$

**System 2**

- $a + b = 10$
- $2a + 2b = 20$

**System 3**

- $a + b = 10$
- $2a + 2b = 24$

# Systems of equations

**System 1**

- $a + b = 10$
- $a + 2b = 12$

**System 2**

- $a + b = 10$
- $2a + 2b = 20$

**System 3**

- $a + b = 10$
- $2a + 2b = 24$

**Unique solution:**

# Systems of equations

**System 1**

- $a + b = 10$
- $a + 2b = 12$

**Unique solution:**

$a = 8$

$b = 2$

**System 2**

- $a + b = 10$
- $2a + 2b = 20$

**System 3**

- $a + b = 10$
- $2a + 2b = 24$

# Systems of equations

**System 1**

- a + b = 10
- a + 2b = 12

**Unique solution:**

a = 8

b = 2

**Complete**

**System 2**

- a + b = 10
- 2a + 2b = 20

**System 3**

- a + b = 10
- 2a + 2b = 24

# Systems of equations

**System 1**

- $a + b = 10$
- $a + 2b = 12$

**Unique solution:**

$a = 8$

$b = 2$

**Complete**

**Non-singular**

**System 2**

- $a + b = 10$
- $2a + 2b = 20$

**System 3**

- $a + b = 10$
- $2a + 2b = 24$

# Systems of equations

**System 1**

- $a + b = 10$
- $a + 2b = 12$

**Unique solution:**

$a = 8$

$b = 2$

**Complete**

**Non-singular**

**System 2**

- $a + b = 10$
- $2a + 2b = 20$

**Infinite solutions**

**System 3**

- $a + b = 10$
- $2a + 2b = 24$

# Systems of equations

**System 1**

- $a + b = 10$
- $a + 2b = 12$

**Unique solution:**

$a = 8$

$b = 2$

**Complete**

**Non-singular**

**System 2**

- $a + b = 10$
- $2a + 2b = 20$

**Infinite solutions**

$a = 8$

$b = 2$

**System 3**

- $a + b = 10$
- $2a + 2b = 24$

# Systems of equations

**System 1**

- $a + b = 10$
- $a + 2b = 12$

**Unique solution:**

$a = 8$

$b = 2$

**Complete**

**Non-singular**

**System 2**

- $a + b = 10$
- $2a + 2b = 20$

**Infinite solutions**

$a = 8$, $7$

$b = 2$, $3$

**System 3**

- $a + b = 10$
- $2a + 2b = 24$

# Systems of equations

**System 1**

- $a + b = 10$
- $a + 2b = 12$

**Unique solution:**

$a = 8$

$b = 2$

**Complete**

**Non-singular**

**System 2**

- $a + b = 10$
- $2a + 2b = 20$

**Infinite solutions**

| | | | |
|---|---|---|---|
| $a = 8$ | , 7 | , 6 |
| $b = 2$ | 3 | 4 |

**System 3**

- $a + b = 10$
- $2a + 2b = 24$

# Systems of equations

**System 1**

- $a + b = 10$
- $a + 2b = 12$

**Unique solution:**

$a = 8$

$b = 2$

**Complete**

**Non-singular**

**System 2**

- $a + b = 10$
- $2a + 2b = 20$

**Infinite solutions**

| | | | |
|---|---|---|---|
| $a = 8$ | 7 | 6 | … |
| $b = 2$ | 3 | 4 | |

**System 3**

- $a + b = 10$
- $2a + 2b = 24$

# Systems of equations

**System 1**

- $a + b = 10$
- $a + 2b = 12$

**Unique solution:**

$a = 8$

$b = 2$

**Complete**

**Non-singular**

**System 2**

- $a + b = 10$
- $2a + 2b = 20$

**Infinite solutions**

| | | | |
|---|---|---|---|
| $a = 8$ | 7 | 6 | … |
| $b = 2$ | 3 | 4 | |

**Redundant**

**System 3**

- $a + b = 10$
- $2a + 2b = 24$

# Systems of equations

**System 1**

- $a + b = 10$
- $a + 2b = 12$

**Unique solution:**

$a = 8$

$b = 2$

**Complete**

**Non-singular**

**System 2**

- $a + b = 10$
- $2a + 2b = 20$

**Infinite solutions**

$a = 8, 7, 6 \ldots$

$b = 2, 3, 4$

**Redundant**

**Singular**

**System 3**

- $a + b = 10$
- $2a + 2b = 24$

# Systems of equations

**System 1**

- $a + b = 10$
- $a + 2b = 12$

**Unique solution:**

$a = 8$

$b = 2$

**Complete**

**Non-singular**

**System 2**

- $a + b = 10$
- $2a + 2b = 20$

**Infinite solutions**

| | | | |
|---|---|---|---|
| $a = 8$ | 7 | 6 | … |
| $b = 2$ | 3 | 4 | |

**Redundant**

**Singular**

**System 3**

- $a + b = 10$
- $2a + 2b = 24$

**No solution**

# Systems of equations

**System 1**

- $a + b = 10$
- $a + 2b = 12$

**Unique solution:**

$a = 8$

$b = 2$

**Complete**

**Non-singular**

**System 2**

- $a + b = 10$
- $2a + 2b = 20$

**Infinite solutions**

$a = 8, 7, 6 \ldots$

$b = 2, 3, 4$

**Redundant**

**Singular**

**System 3**

- $a + b = 10$
- $2a + 2b = 24$

**No solution**

**Contradictory**

# Systems of equations

**System 1**

- $a + b = 10$
- $a + 2b = 12$

**Unique solution:**

$a = 8$

$b = 2$

**Complete**

**Non-singular**

**System 2**

- $a + b = 10$
- $2a + 2b = 20$

**Infinite solutions**

$a = 8, 7, 6 \ldots$

$b = 2, 3, 4$

**Redundant**

**Singular**

**System 3**

- $a + b = 10$
- $2a + 2b = 24$

**No solution**

**Contradictory**

**Singular**

# What is a linear equation?

**Linear**

**Non-linear**

# What is a linear equation?

**Linear**

$a + b = 10$

**Non-linear**

# What is a linear equation?

**Linear**

$a + b = 10$

$2a + 3b = 15$

**Non-linear**

# What is a linear equation?

**Linear**

$a + b = 10$

$2a + 3b = 15$

$3.4a - 48.99b + 2c = 122.5$

**Non-linear**

# What is a linear equation?

**Linear**

$$a + b = 10$$

$$2a + 3b = 15$$

$$\boxed{3.4}a - \boxed{48.99}b + \boxed{2}c = \boxed{122.5}$$

Numbers

**Non-linear**

# What is a linear equation?

**Linear**

$$a + b = 10$$

$$2a + 3b = 15$$

$$\boxed{3.4}a - \boxed{48.99}b + \boxed{2}c = \boxed{122.5}$$

Numbers

**Non-linear**

$$a^2 + b^2 = 10$$

# What is a linear equation?

**Linear**

$$a + b = 10$$

$$2a + 3b = 15$$

$$\boxed{3.4}a - \boxed{48.99}b + \boxed{2}c = \boxed{122.5}$$

Numbers

**Non-linear**

$$a^2 + b^2 = 10$$

$$\sin(a) + b^5 = 15$$

# What is a linear equation?

**Linear**

$$a + b = 10$$

$$2a + 3b = 15$$

$$\boxed{3.4}a - \boxed{48.99}b + \boxed{2}c = \boxed{122.5}$$

Numbers

**Non-linear**

$$a^2 + b^2 = 10$$

$$\sin(a) + b^5 = 15$$

$$2^a - 3^b = 0$$

# What is a linear equation?

**Linear**

$$a + b = 10$$

$$2a + 3b = 15$$

$$\boxed{3.4}a - \boxed{48.99}b + \boxed{2}c = \boxed{122.5}$$

Numbers

**Non-linear**

$$a^2 + b^2 = 10$$

$$\sin(a) + b^5 = 15$$

$$2^a - 3^b = 0$$

$$ab^2 + \frac{b}{a} - \frac{3}{b} - \log(c) = 4^a$$

DeepLearning.AI

# System of Linear Equations

## System of equations as lines

# Linear equation $\rightarrow$ line

# Linear equation → line

$a + b = 10$

# Linear equation → line

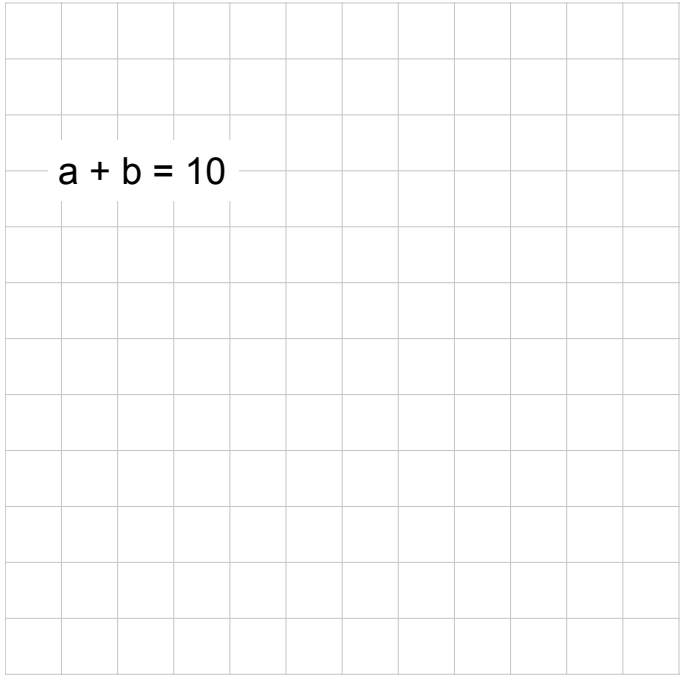

# Linear equation → line

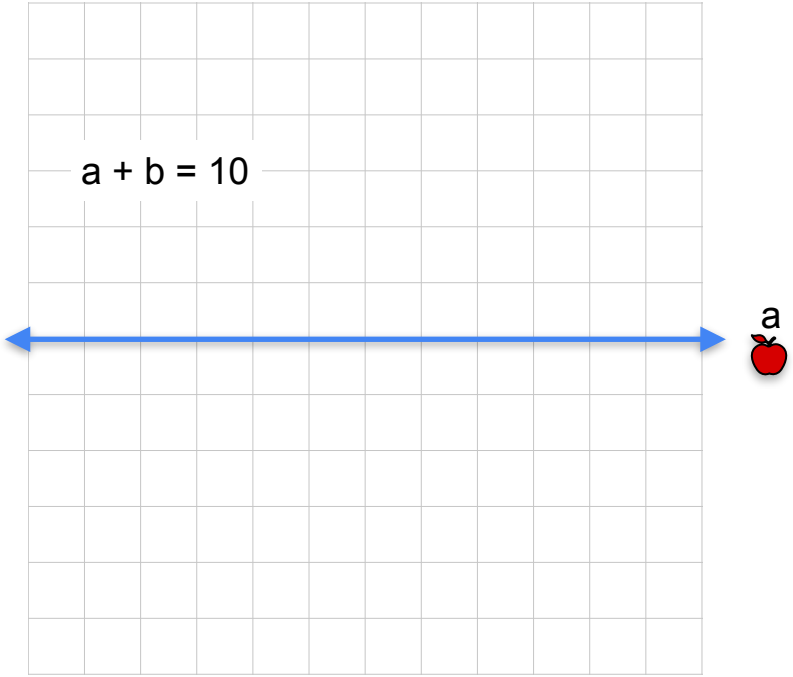

# Linear equation → line

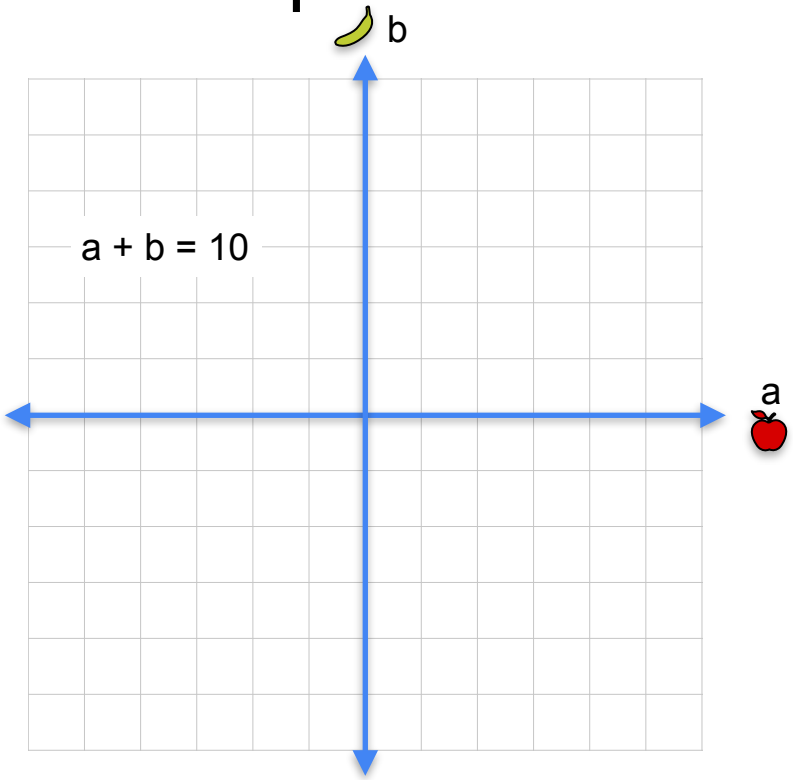

# Linear equation → line

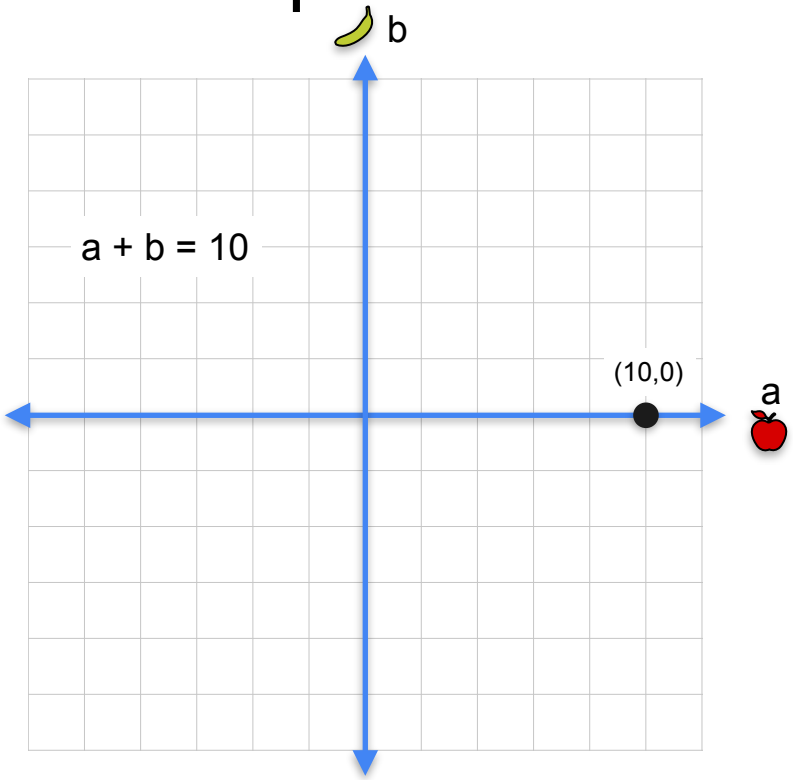

# Linear equation → line

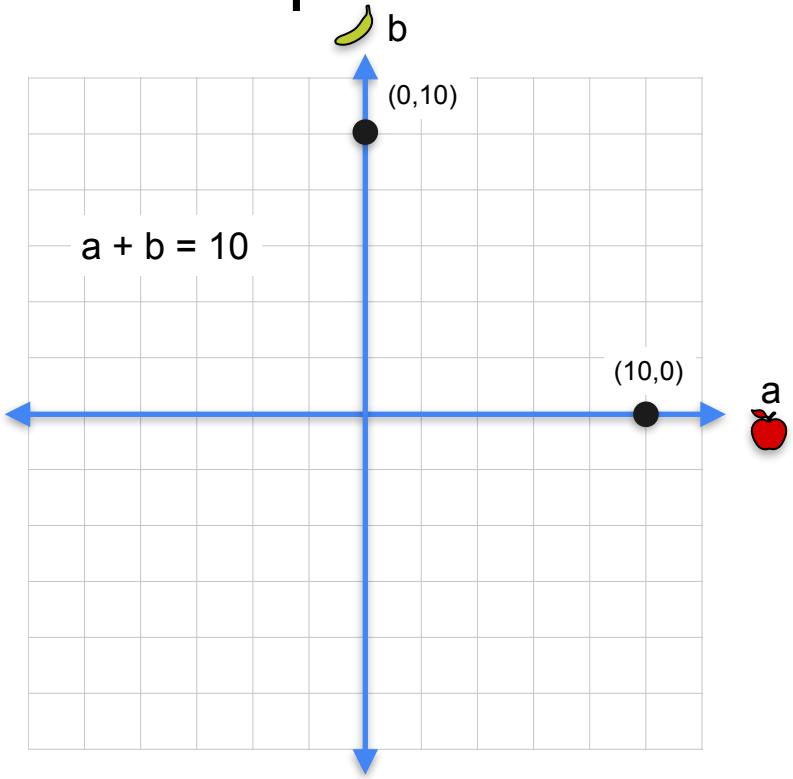

# Linear equation → line

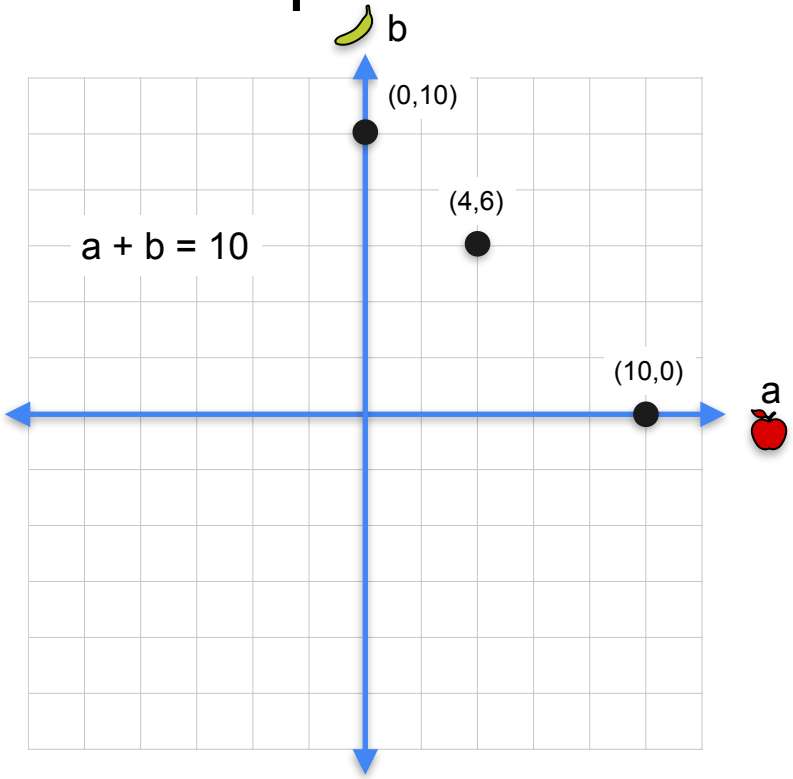

# Linear equation → line

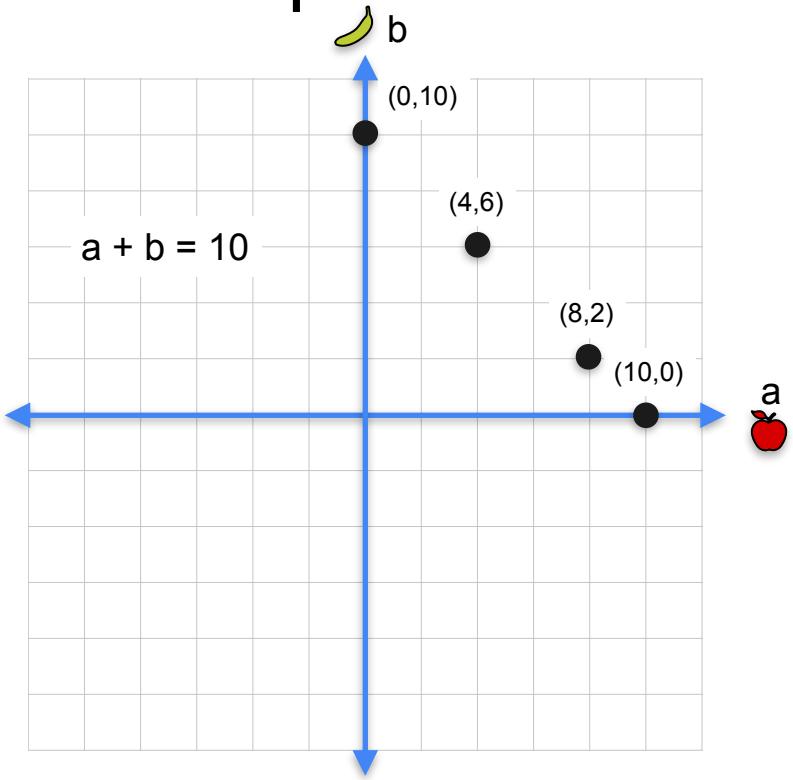

# Linear equation → line

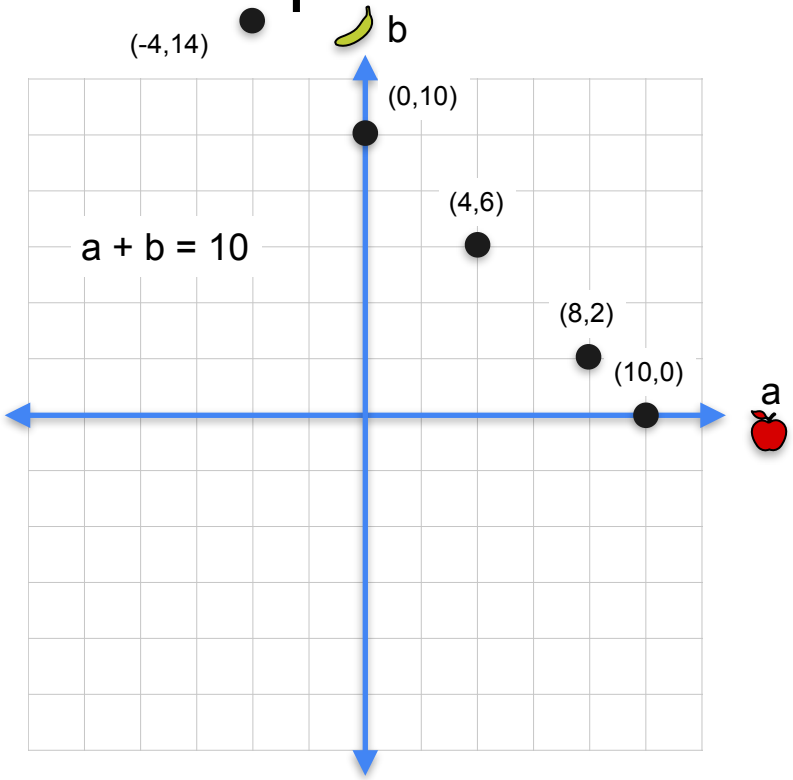

# Linear equation → line

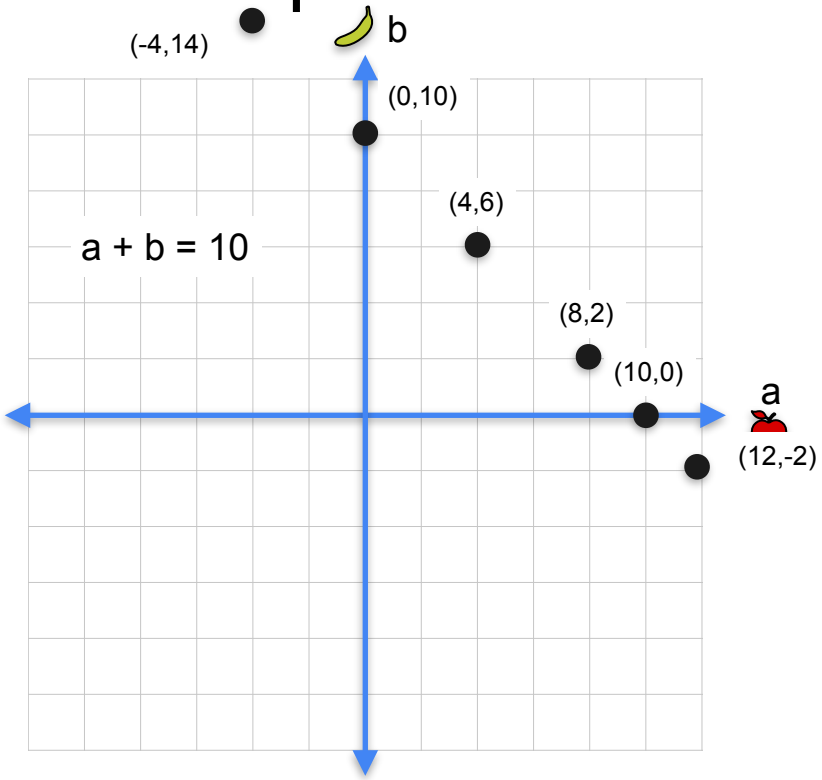

# Linear equation → line

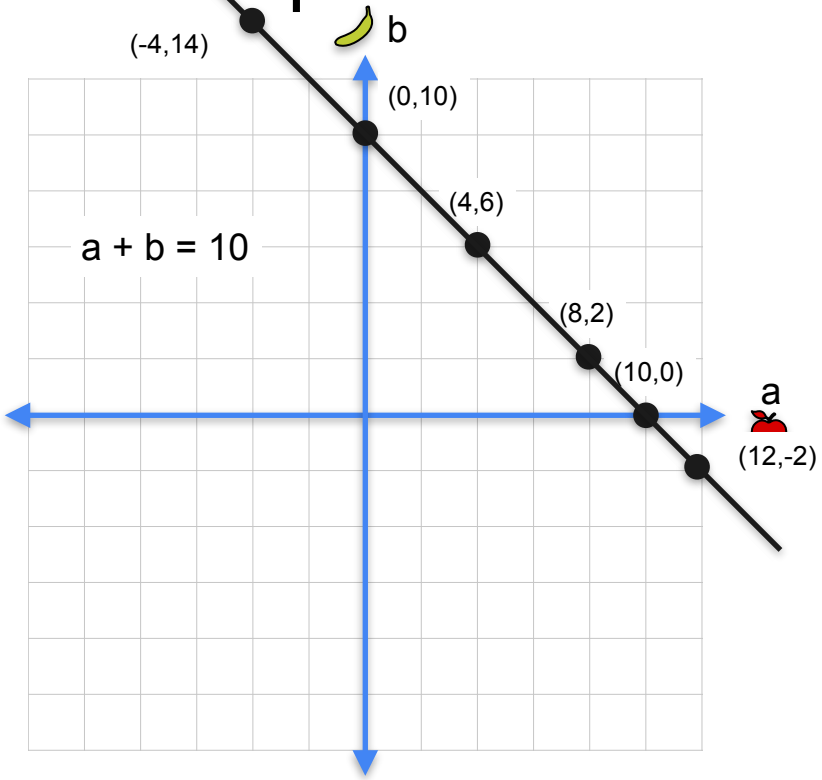

# Linear equation → line

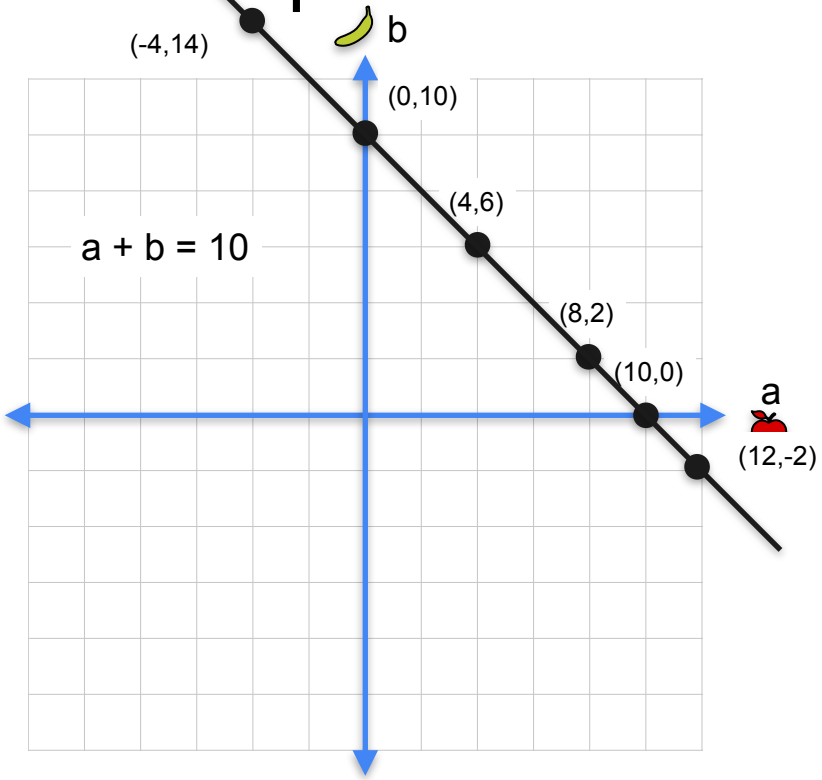


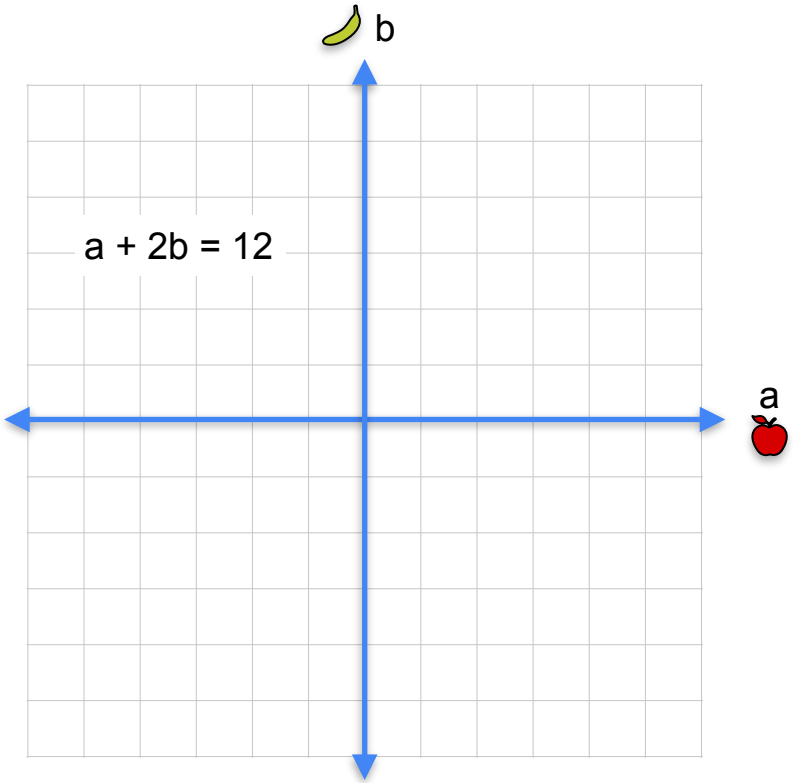

# Linear equation → line

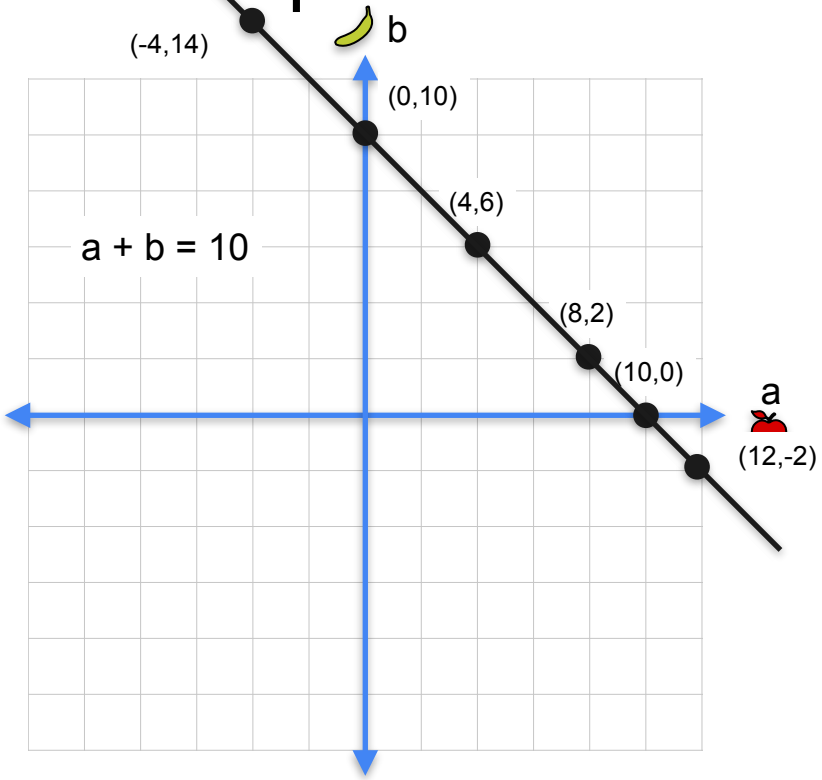


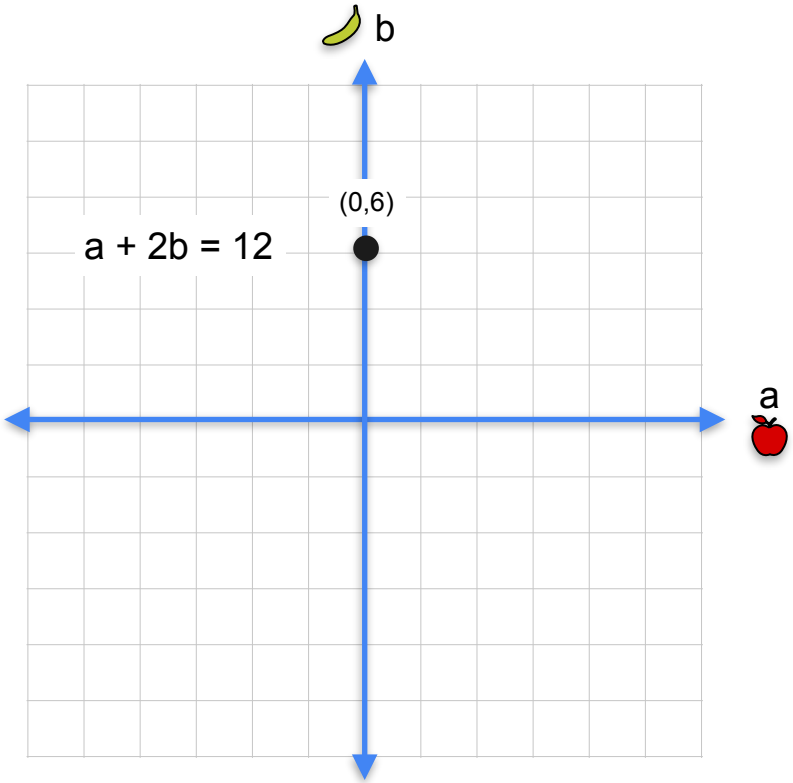

# Linear equation → line

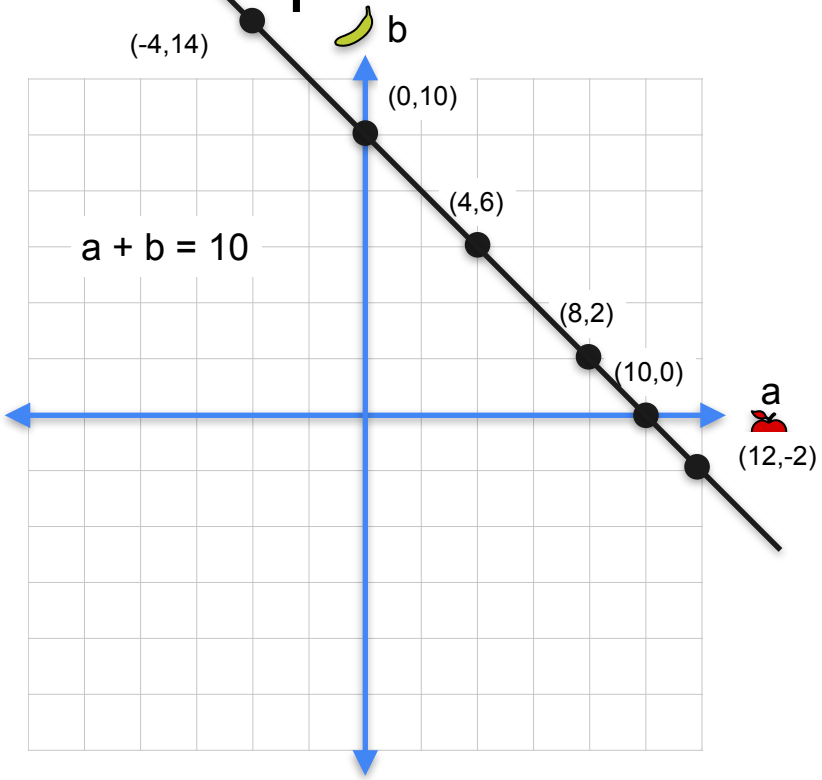


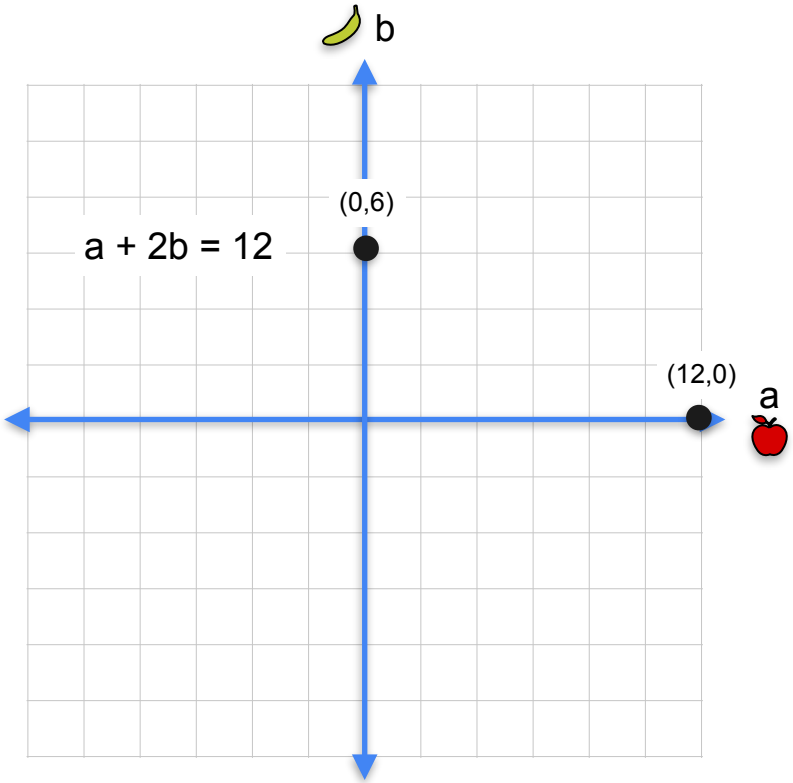

# Linear equation → line

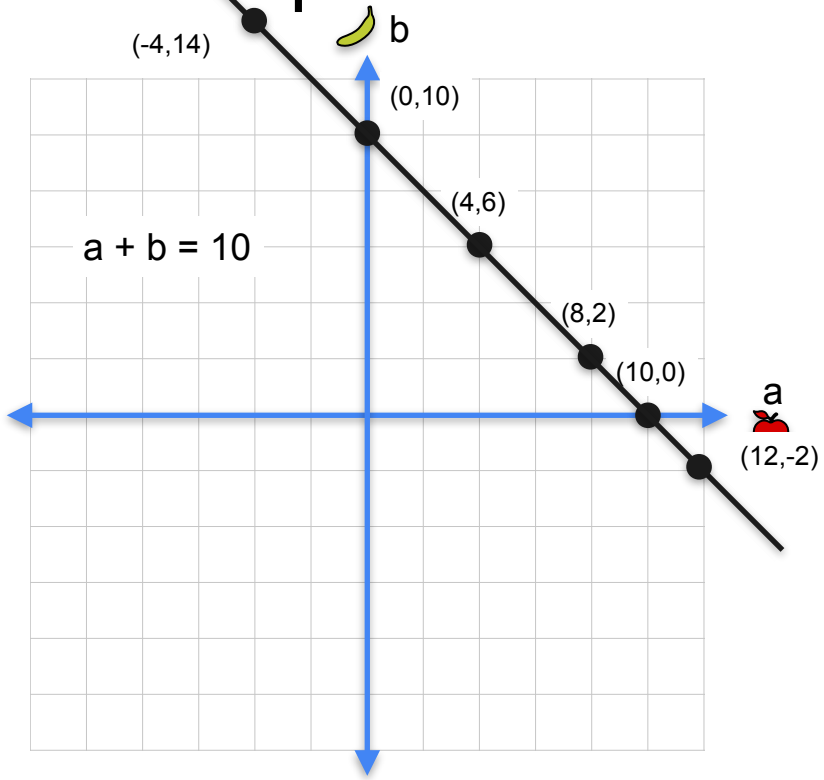


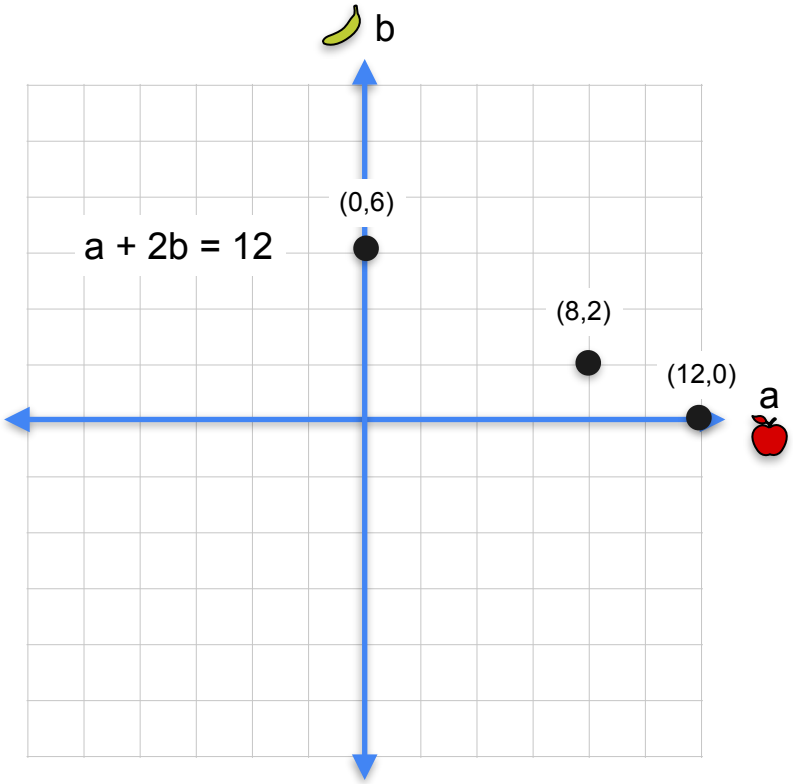

# Linear equation → line

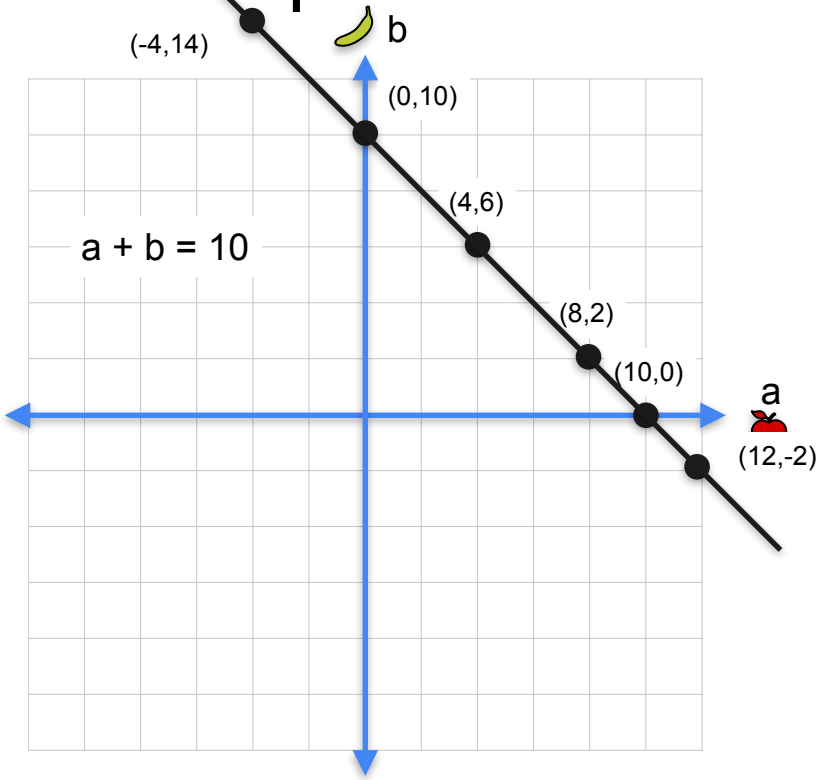


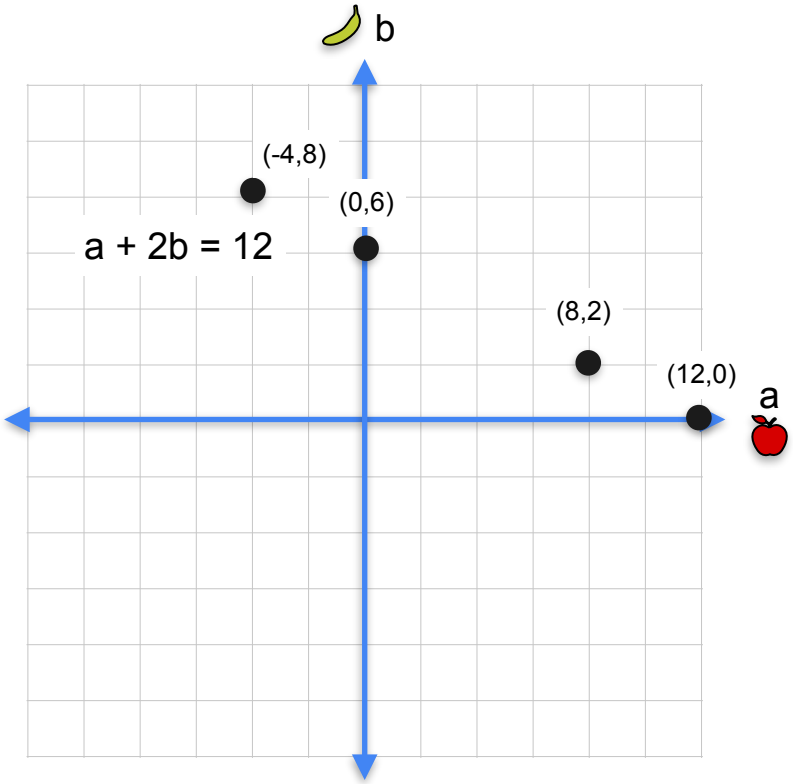

# Linear equation → line

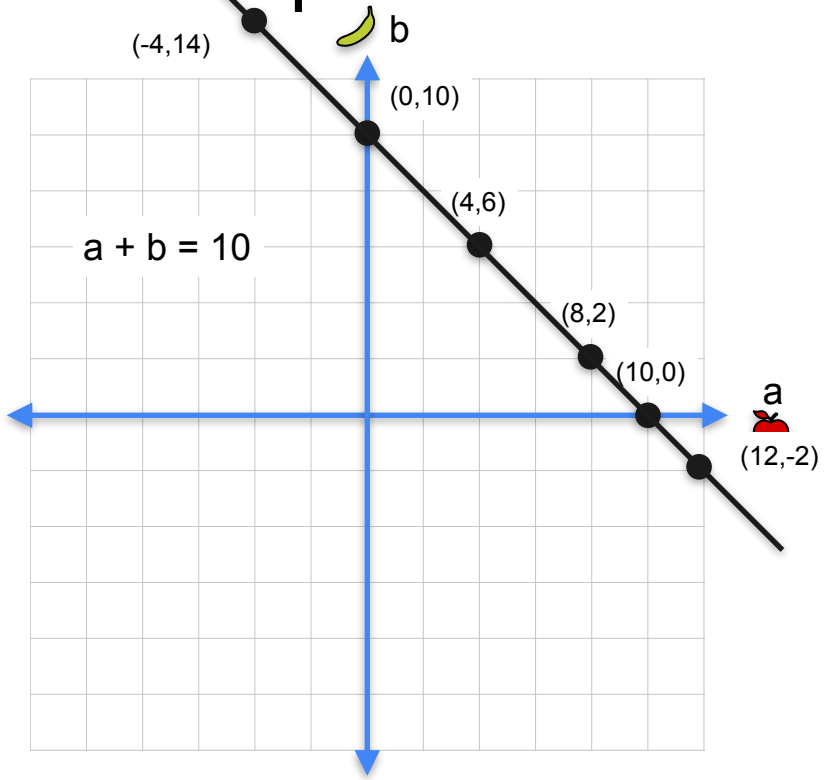


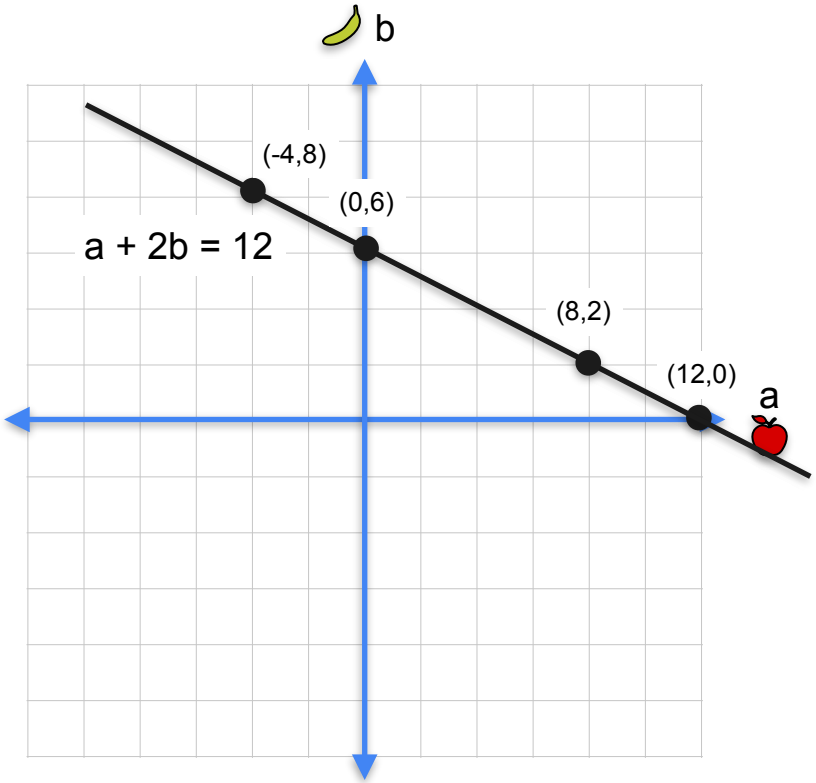

# Linear equation → line

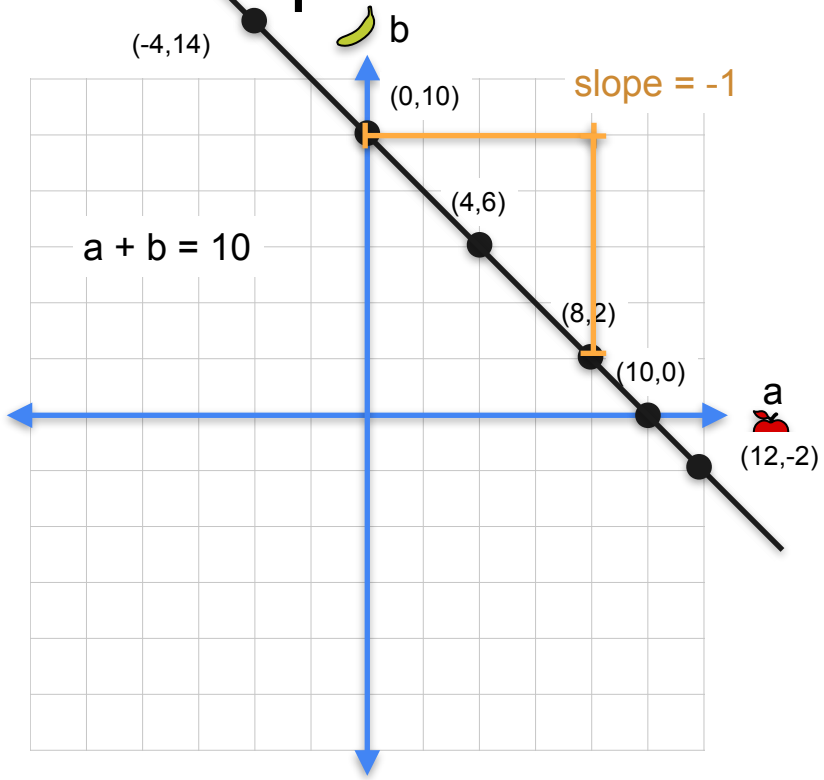


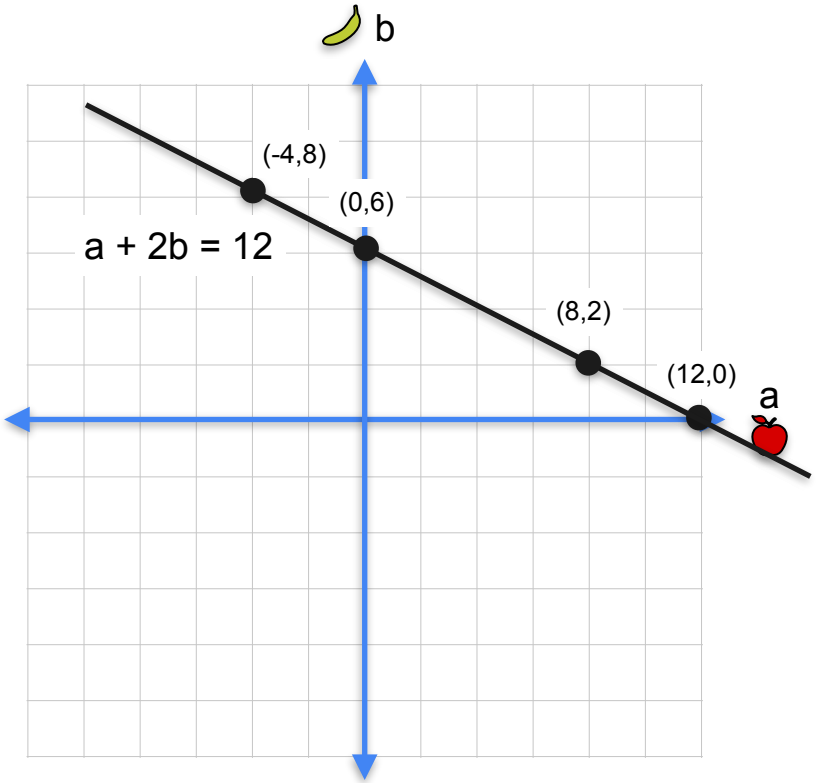

# Linear equation → line

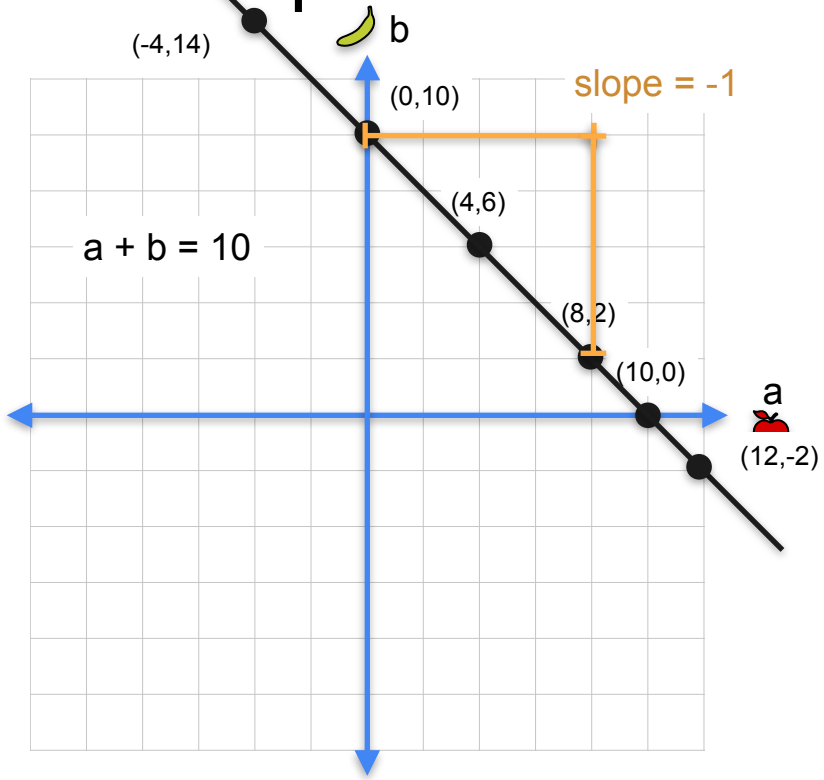


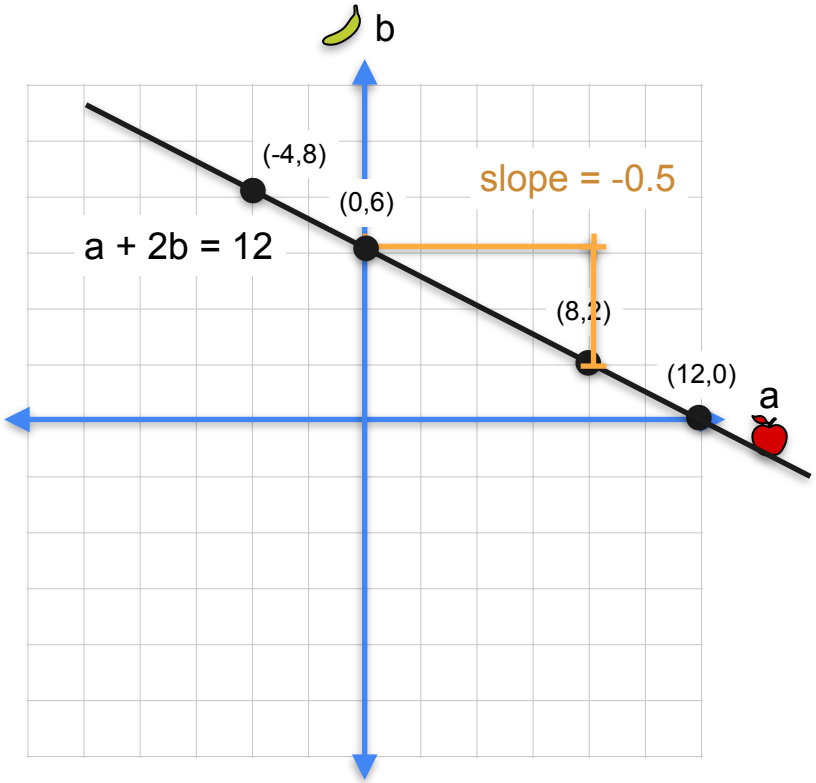

# Linear equation → line

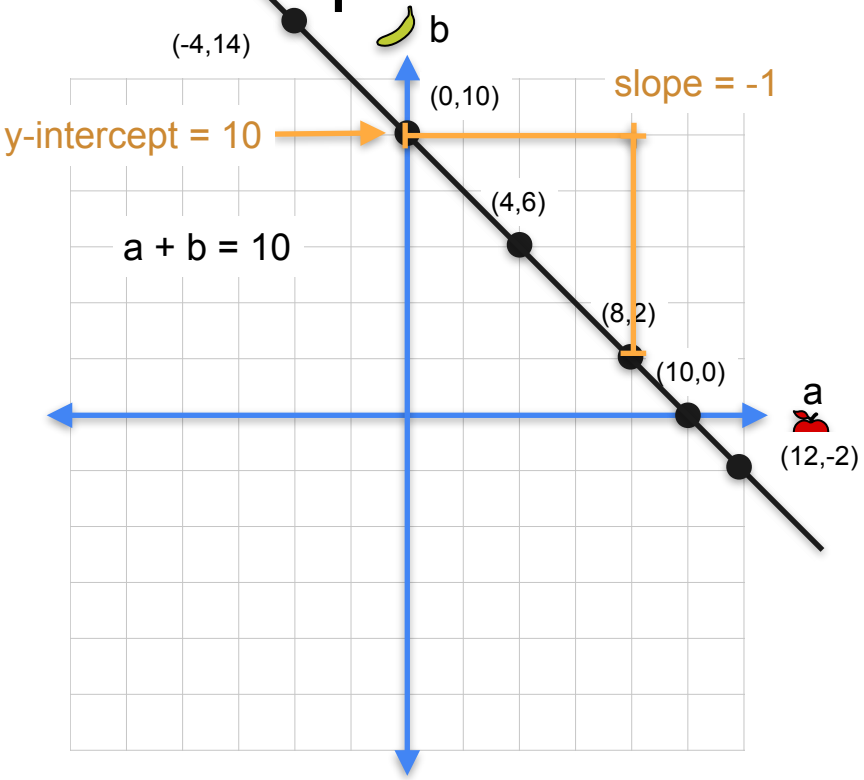


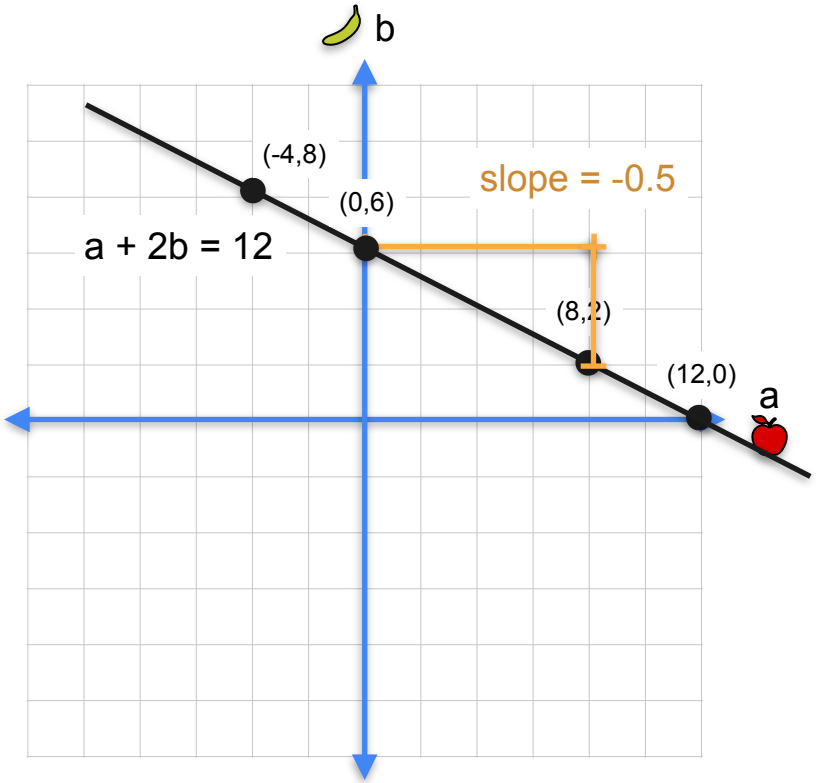

# Linear equation → line

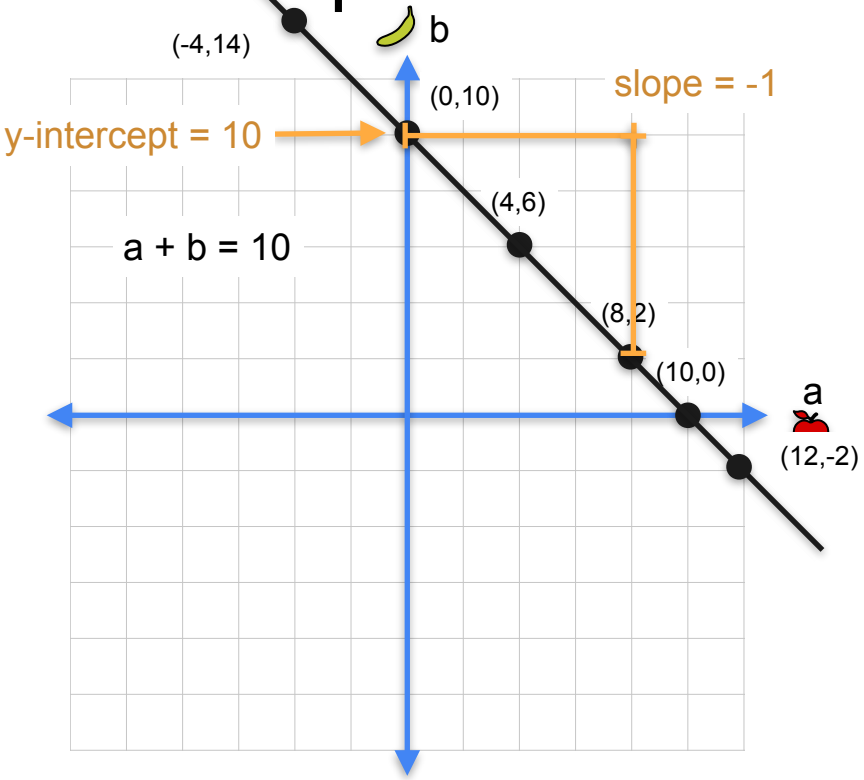


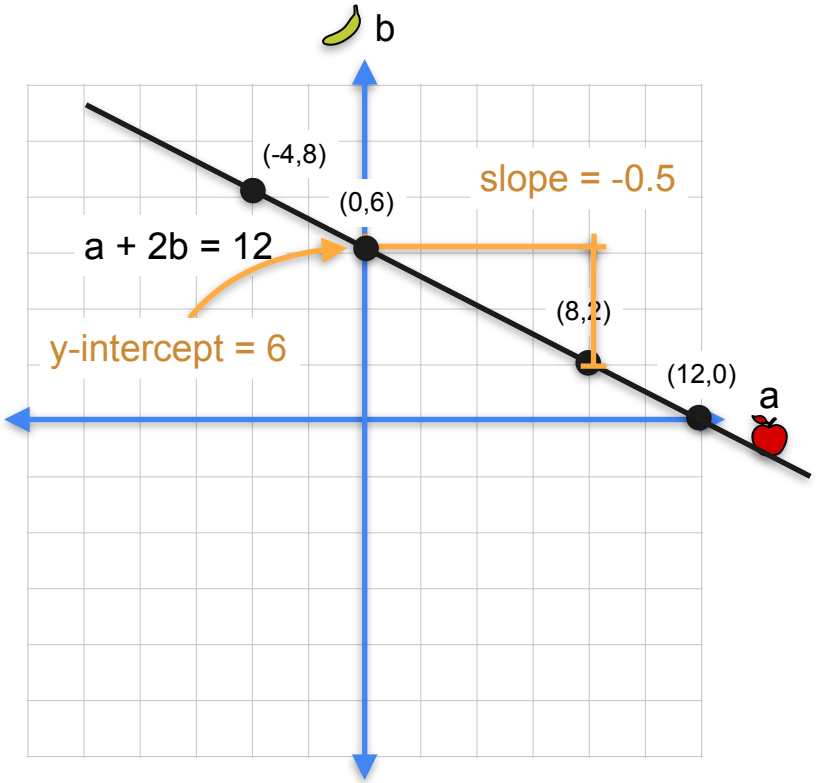

# Linear equation → line

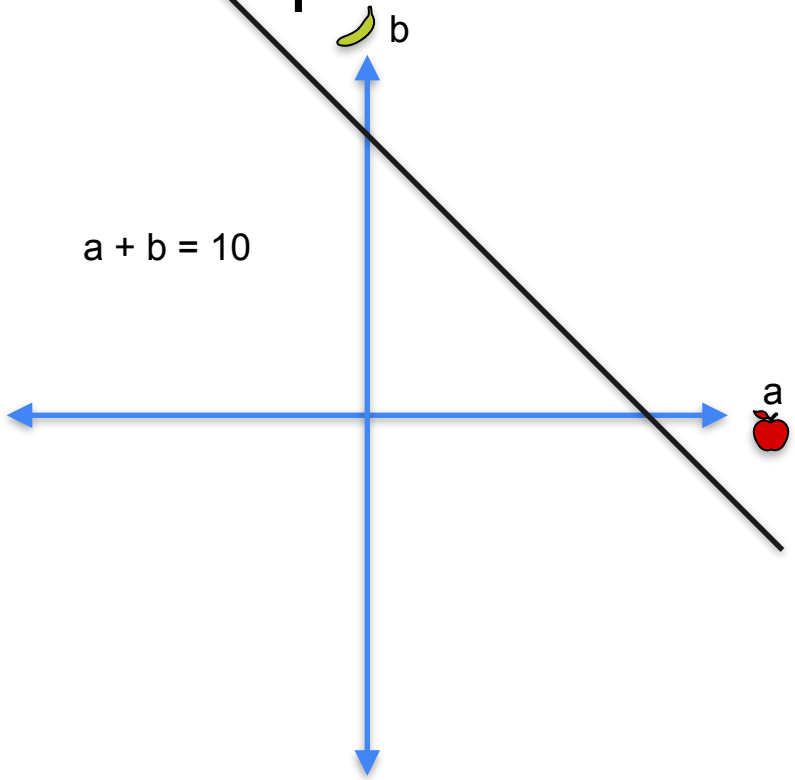


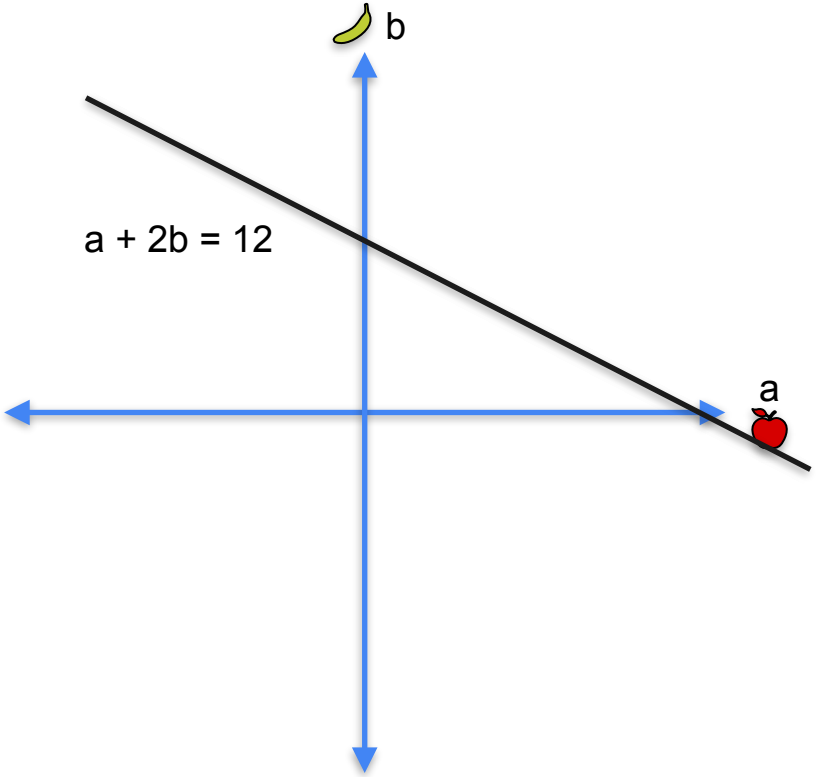

# Linear equation → line

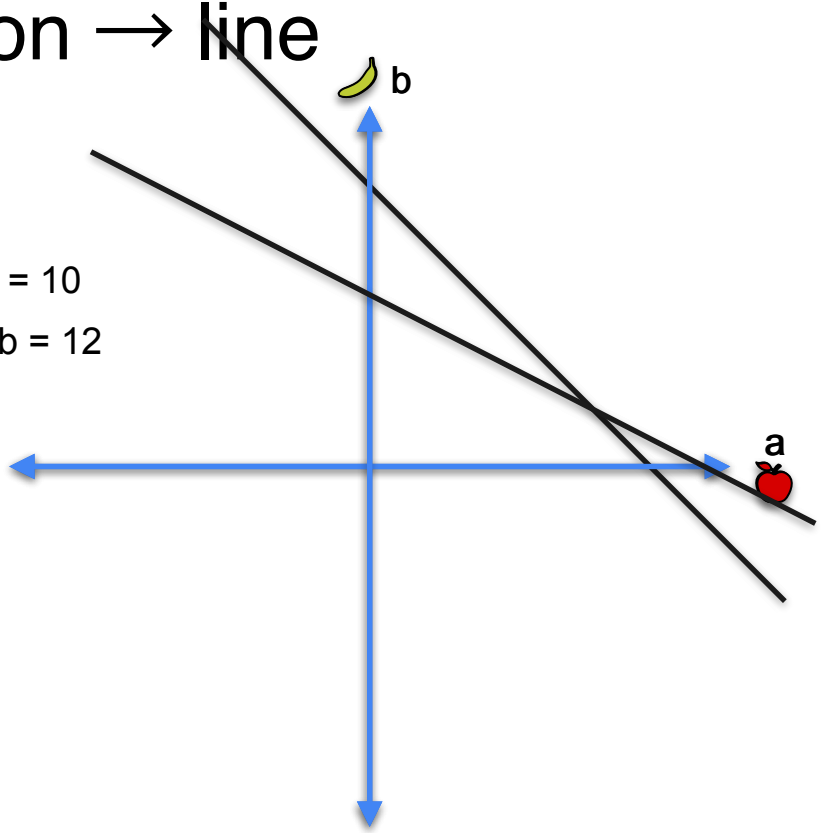

$a + b = 10$

$a + 2b = 12$

# Linear equation → line

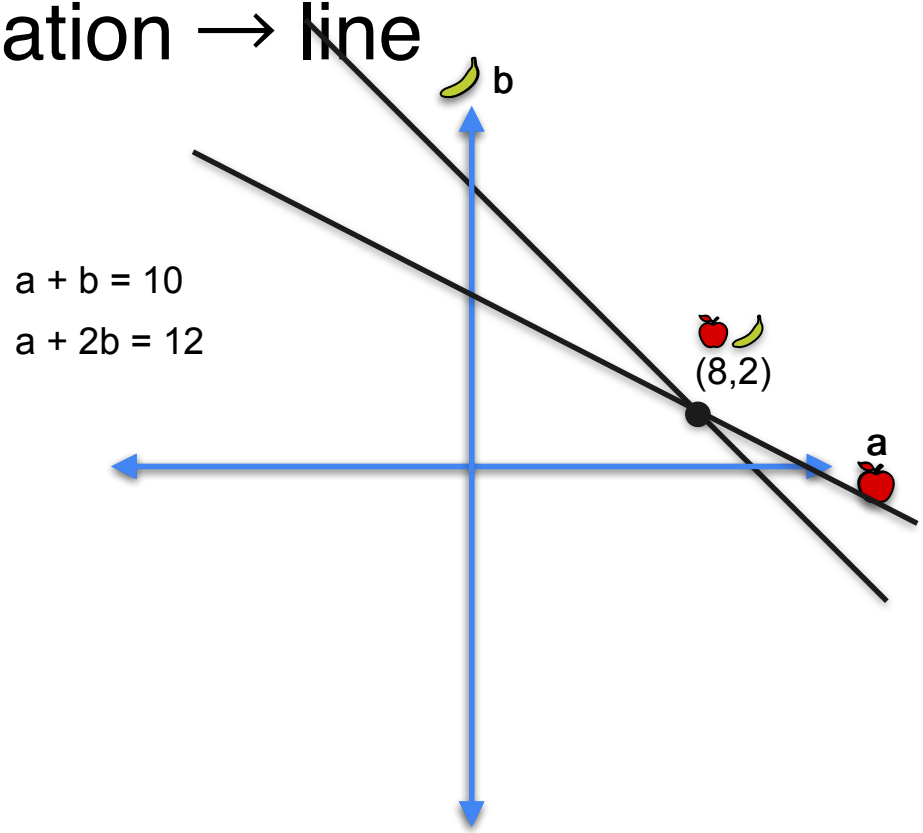

# Linear equation → line

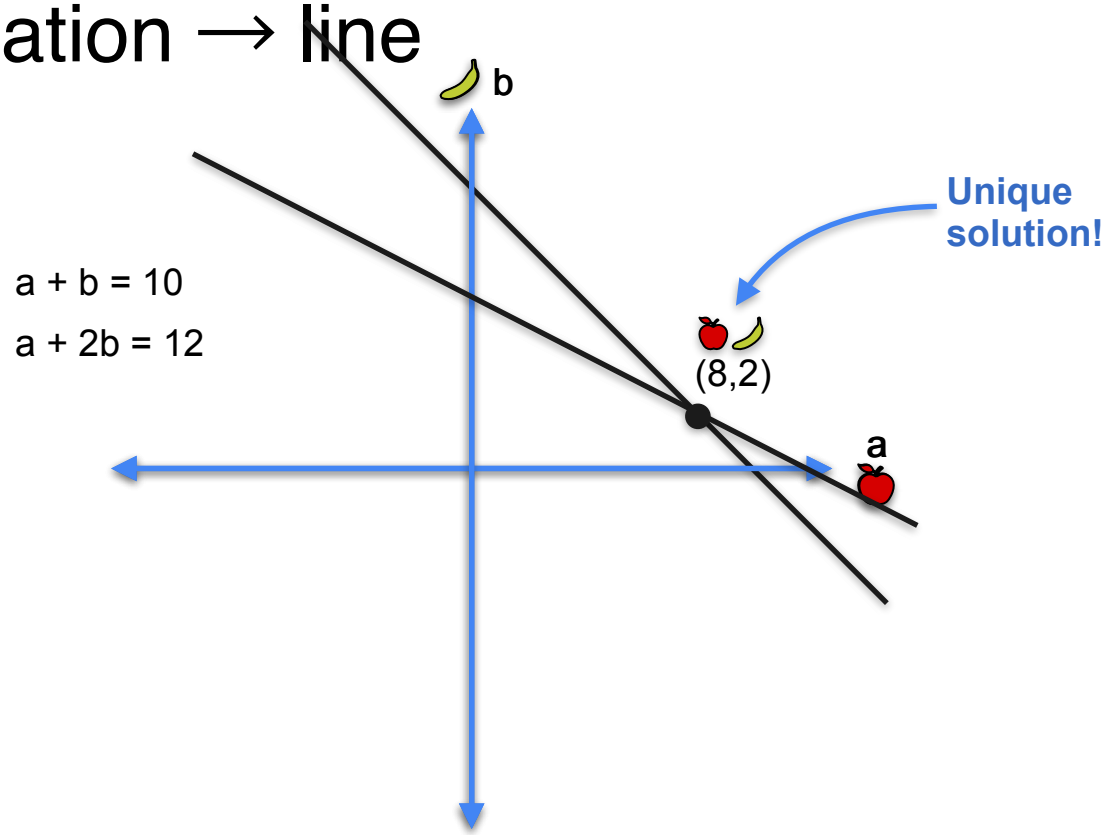

# Linear equation → line

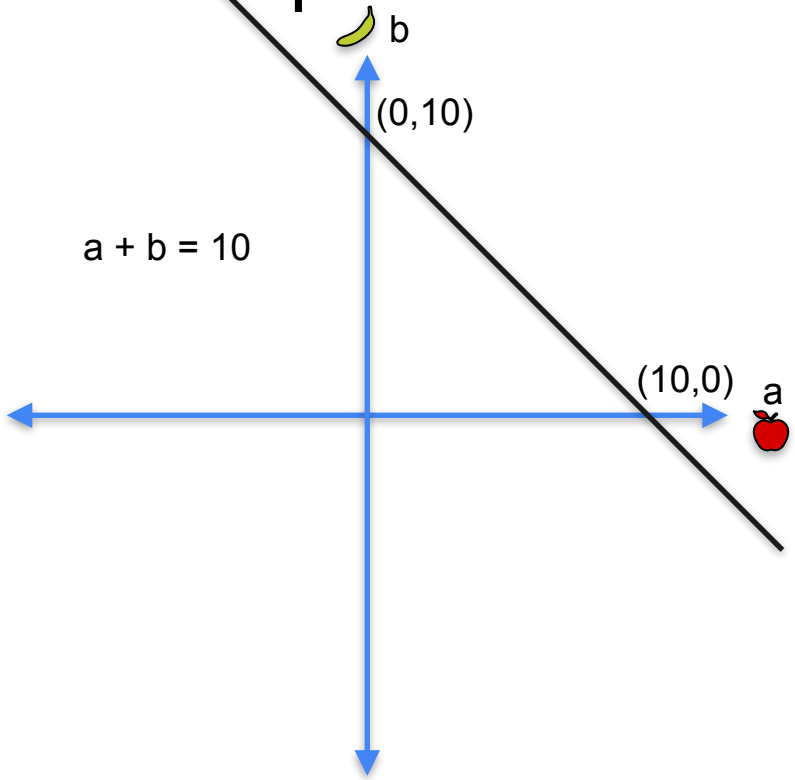


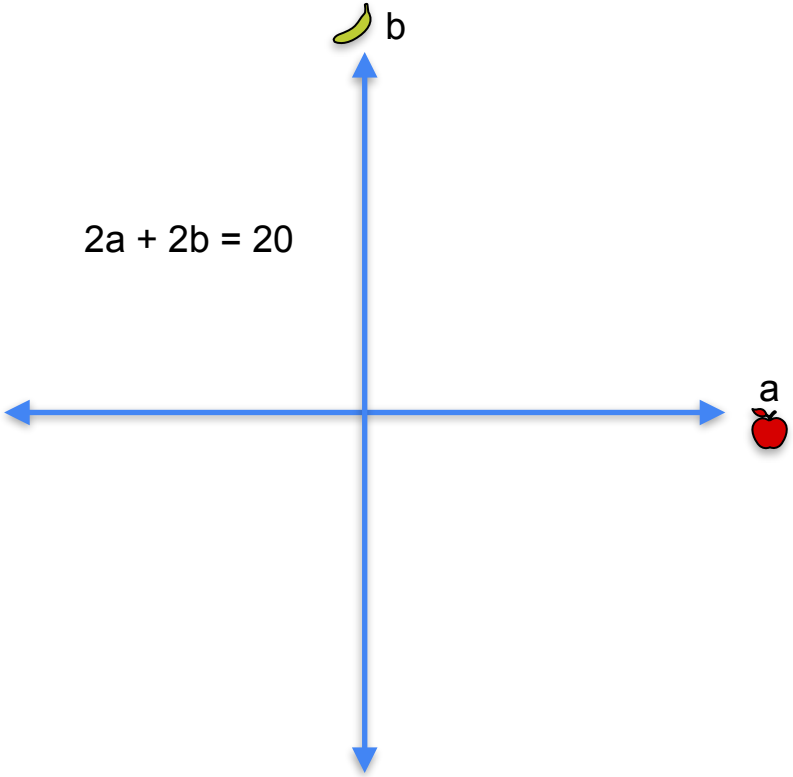

# Linear equation → line

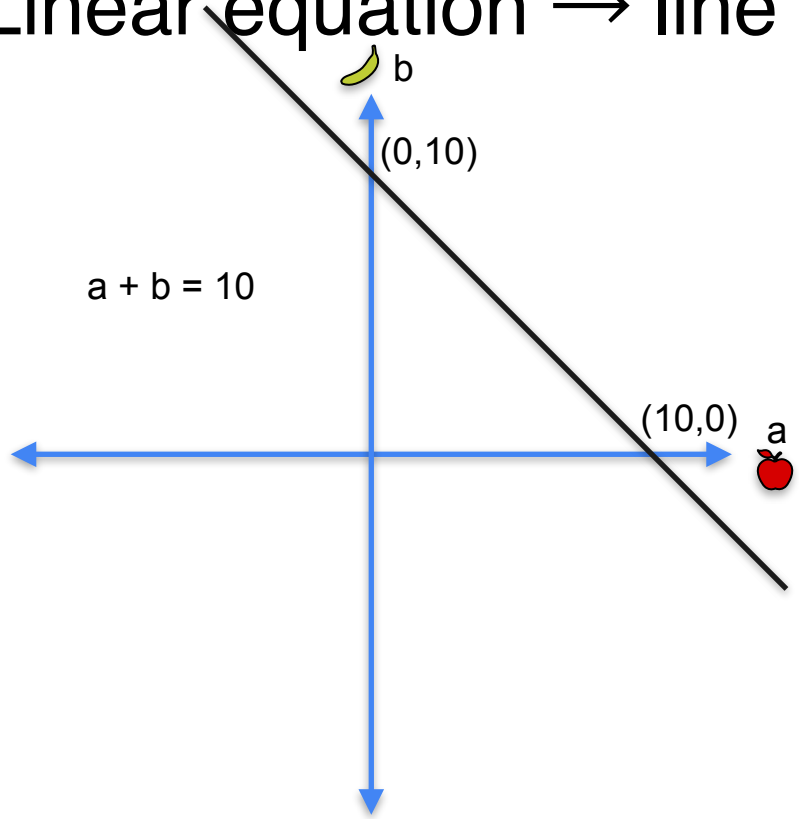


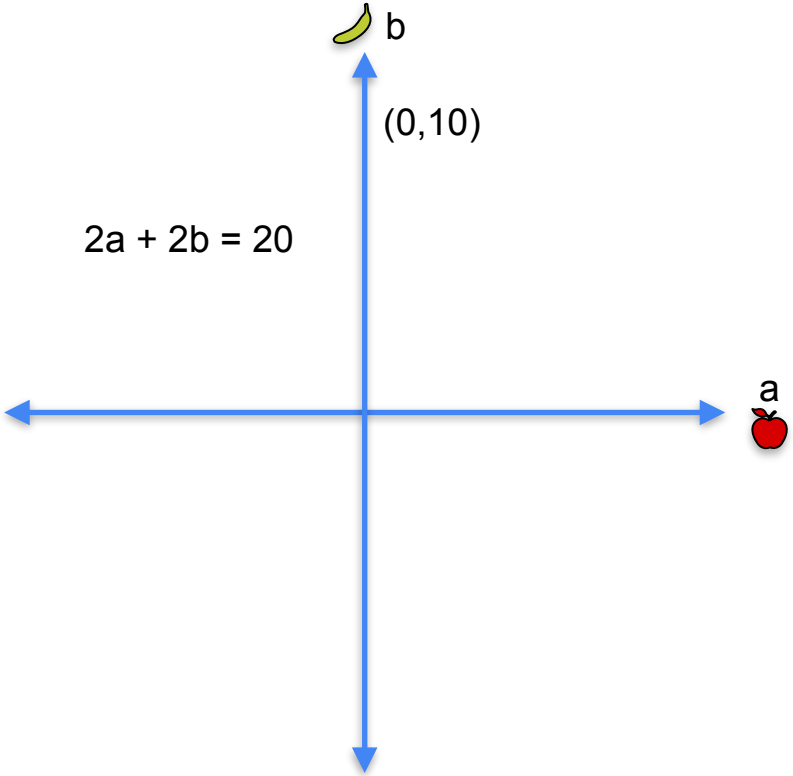

# Linear equation → line

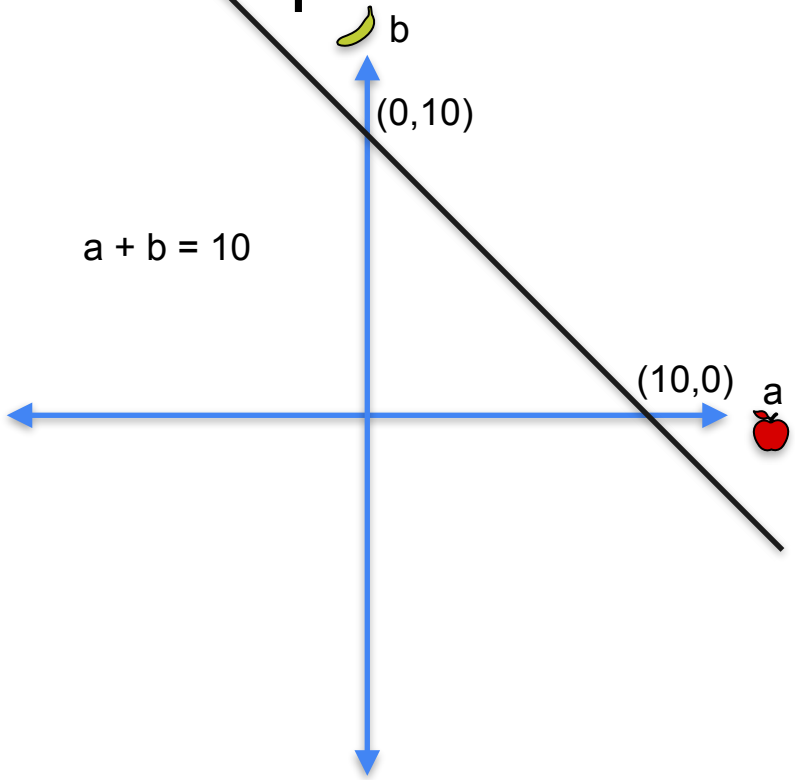


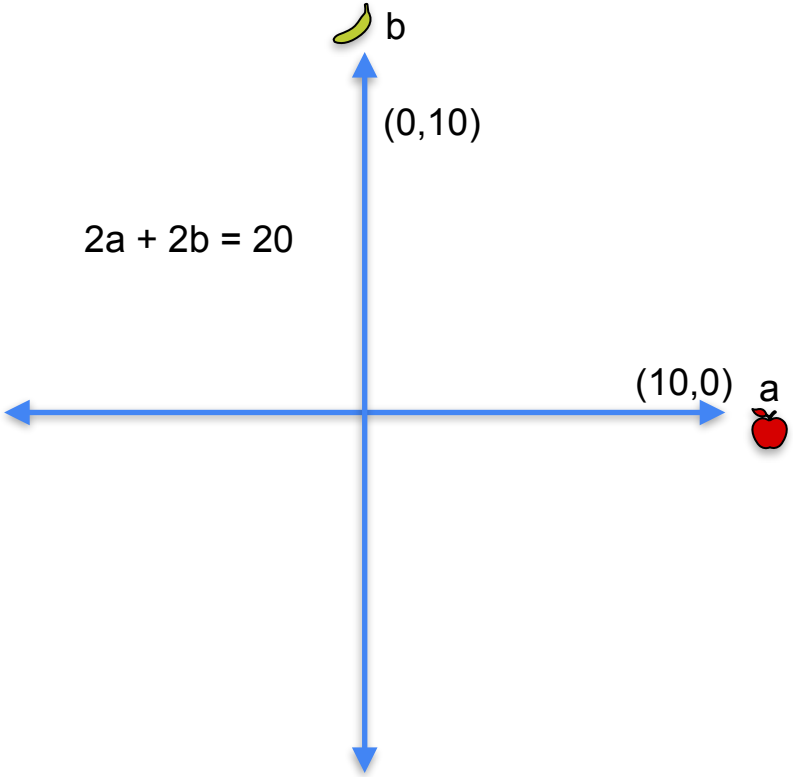

# Linear equation → line

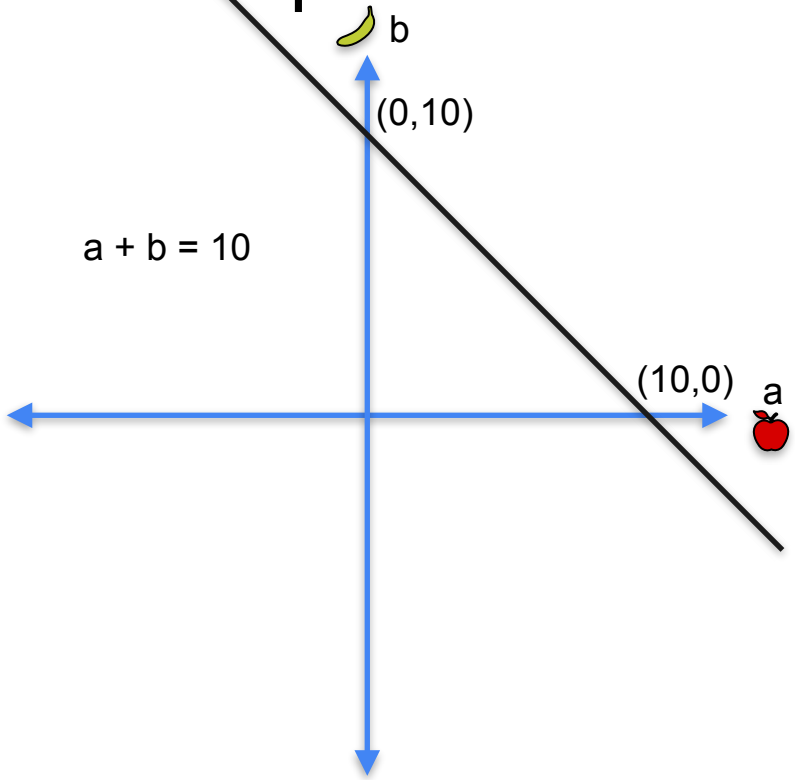


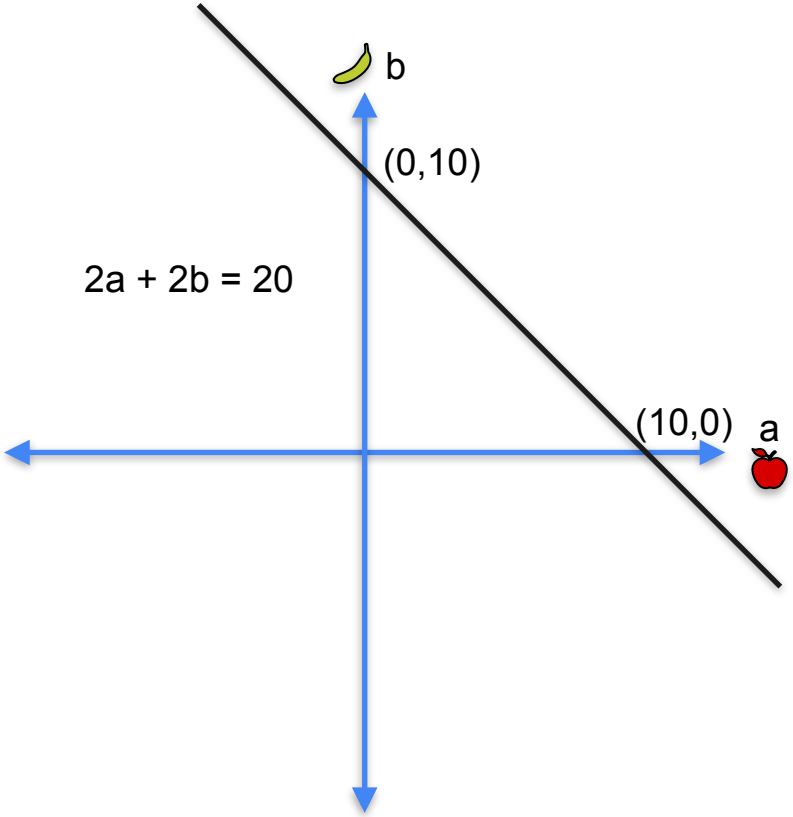

# Linear equation → line

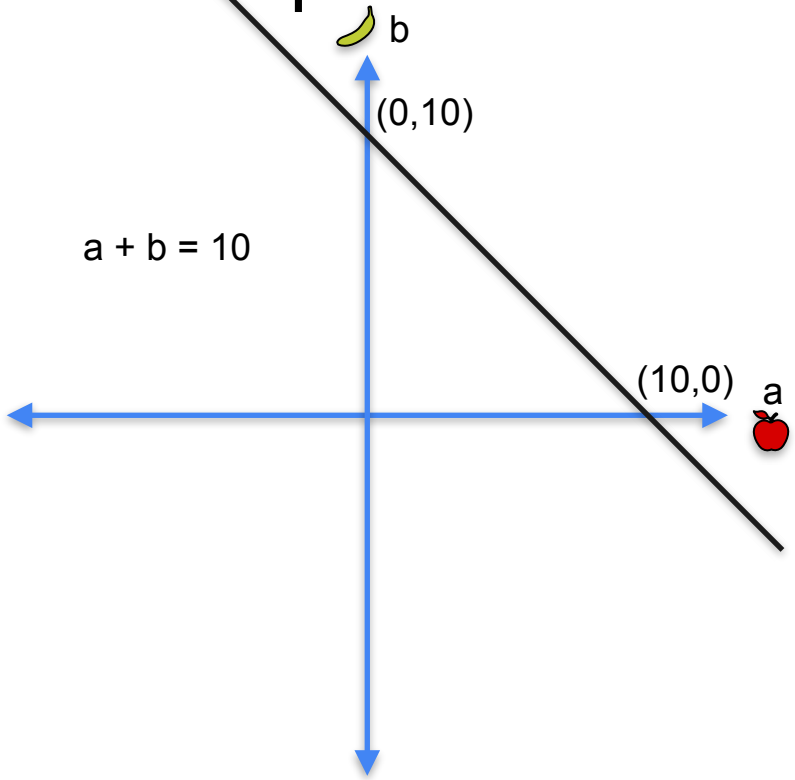


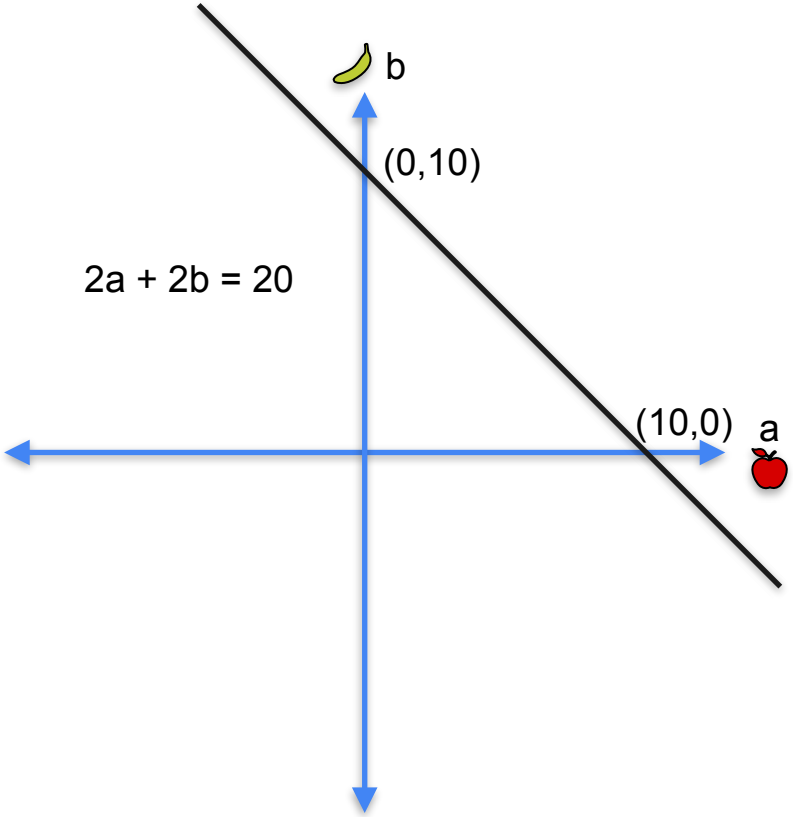

# Linear equation → line

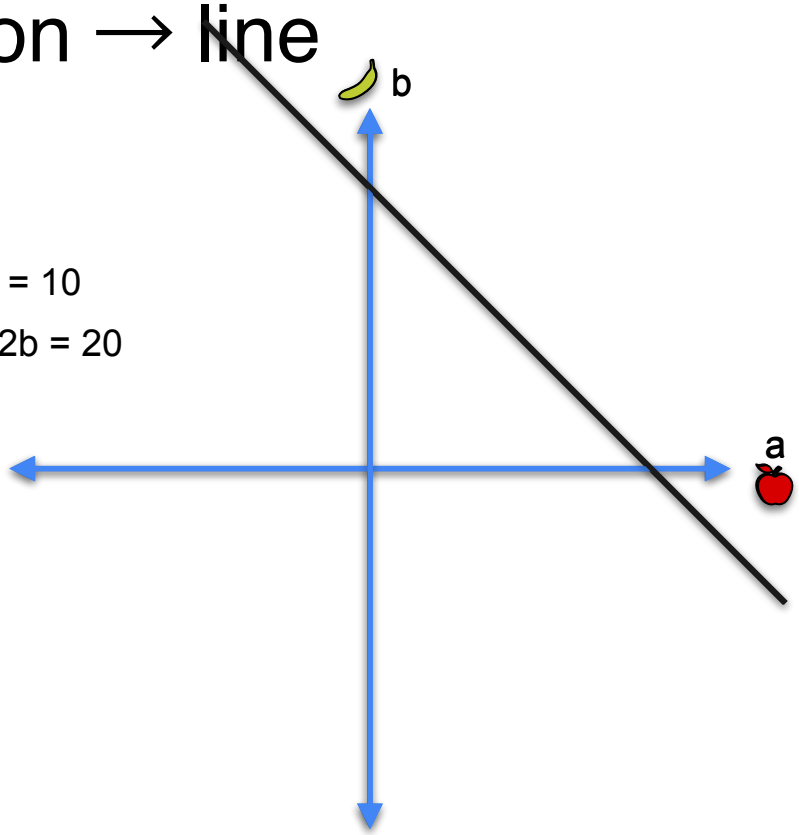

$a + b = 10$

$2a + 2b = 20$

# Linear equation → line

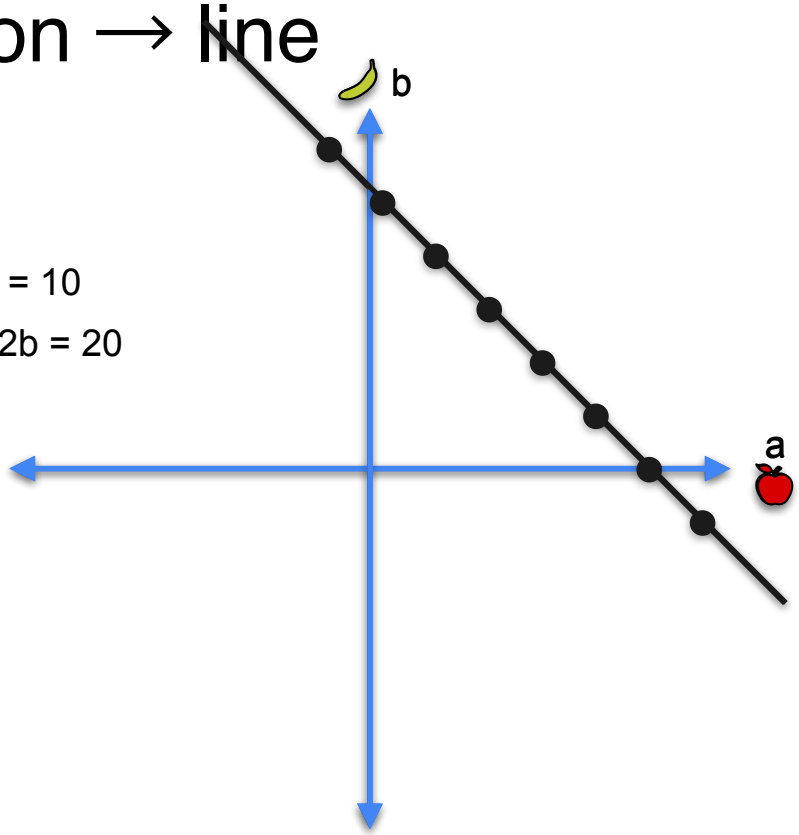

$a + b = 10$

$2a + 2b = 20$

# Linear equation → line

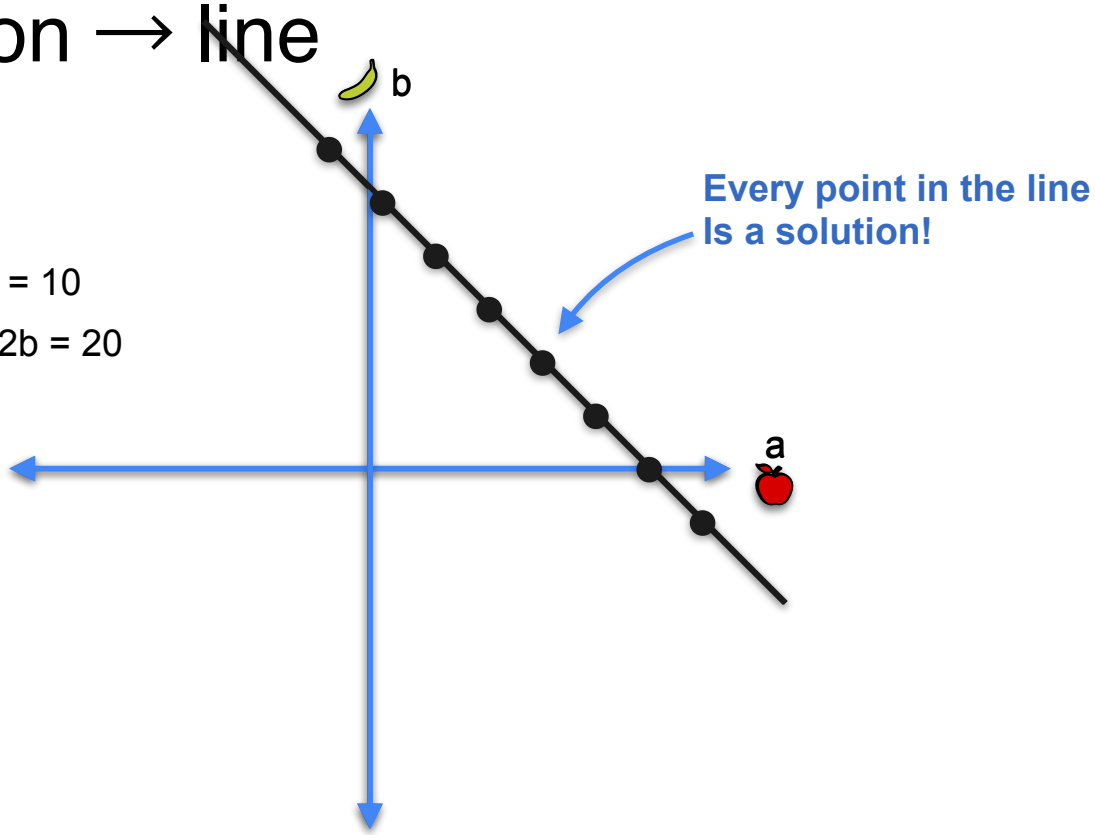

$a + b = 10$

$2a + 2b = 20$

# Linear equation → line

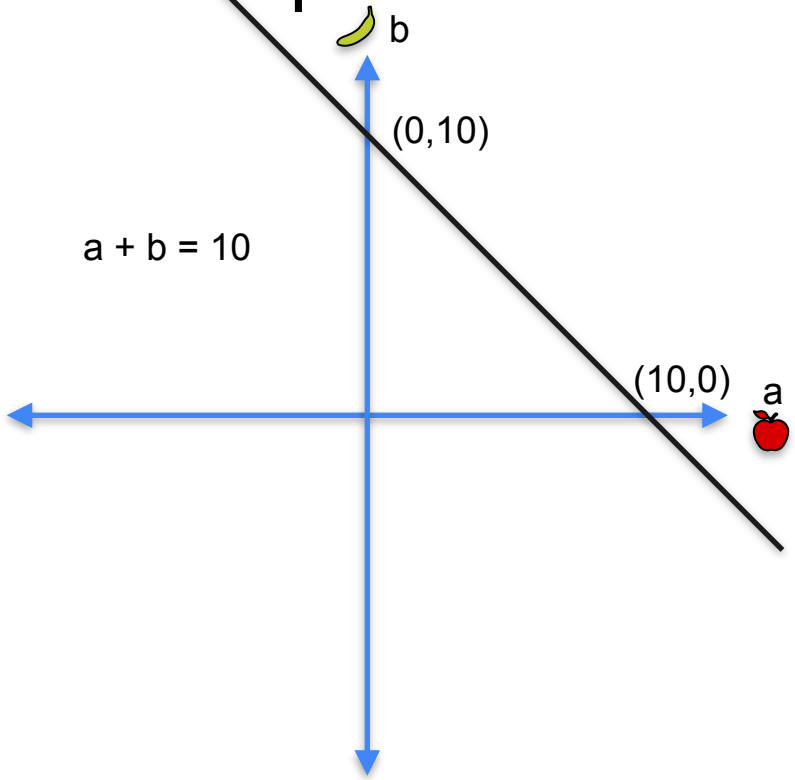


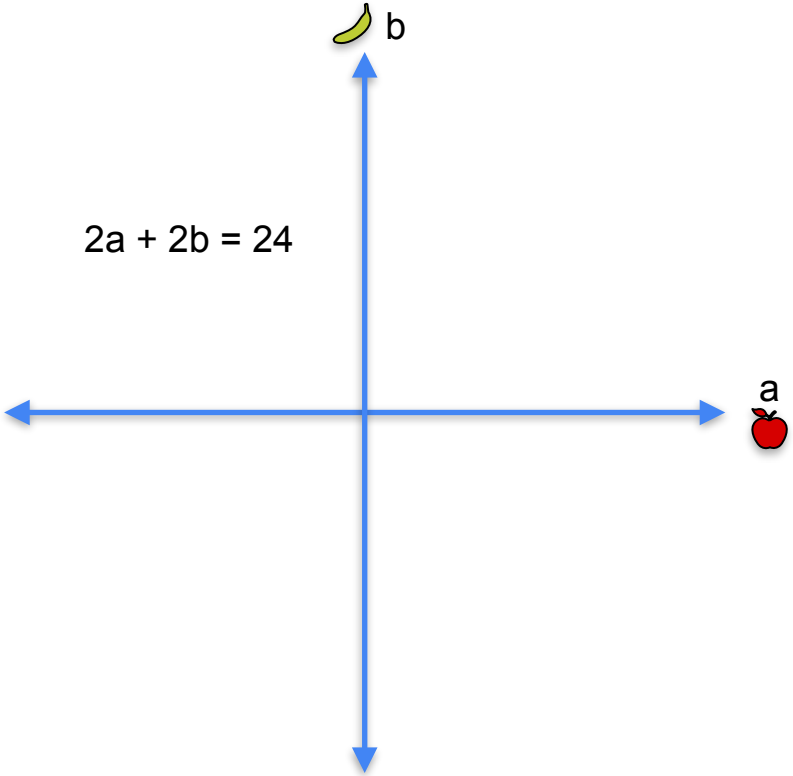

# Linear equation → line

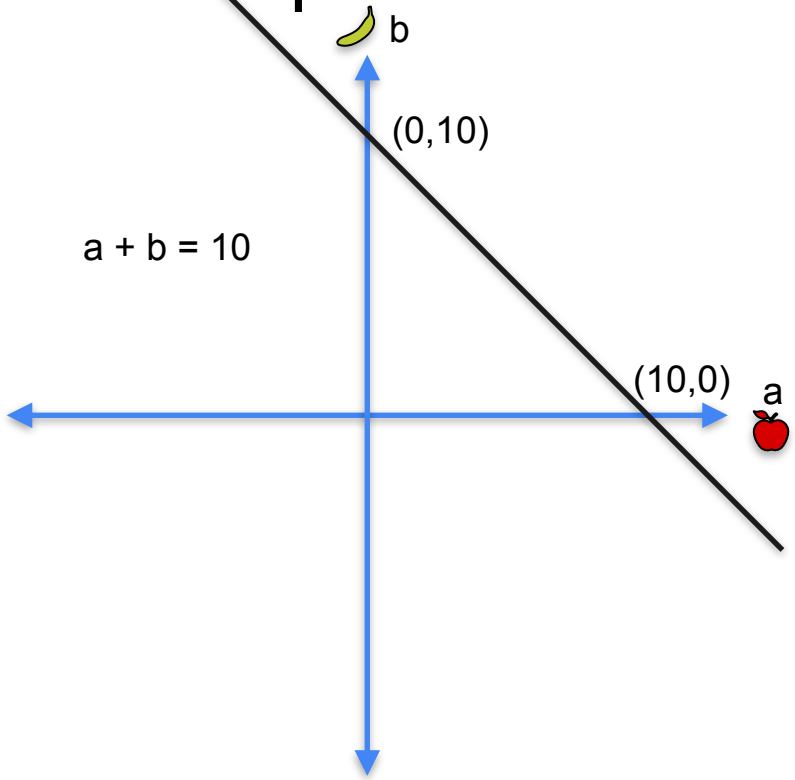


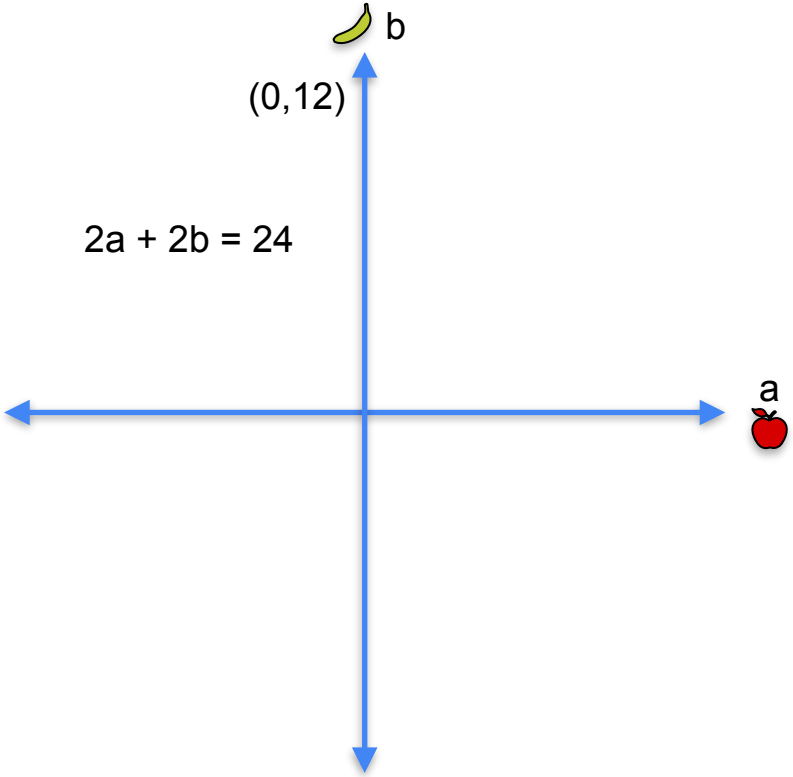

# Linear equation → line

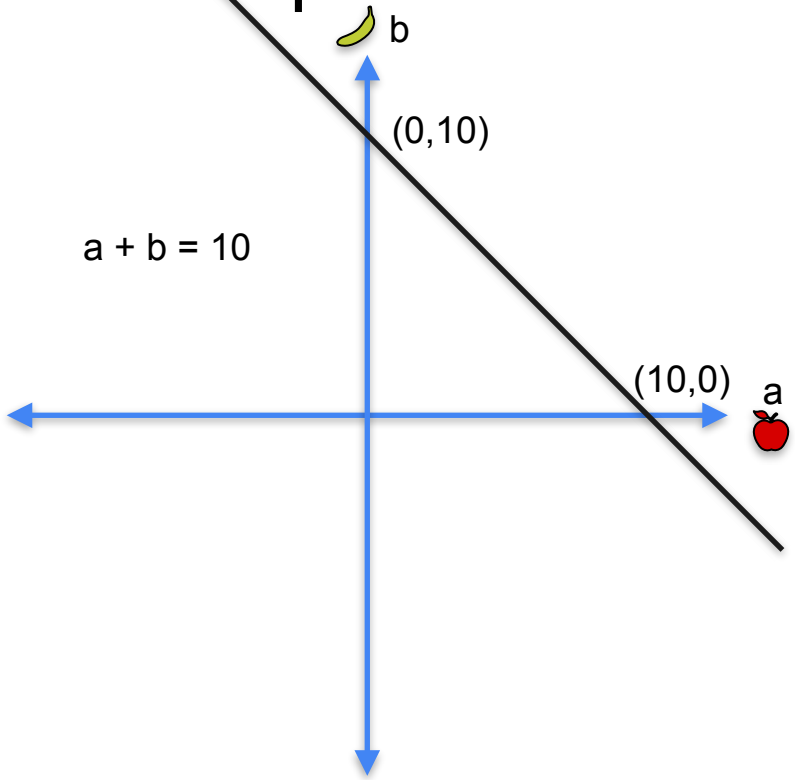


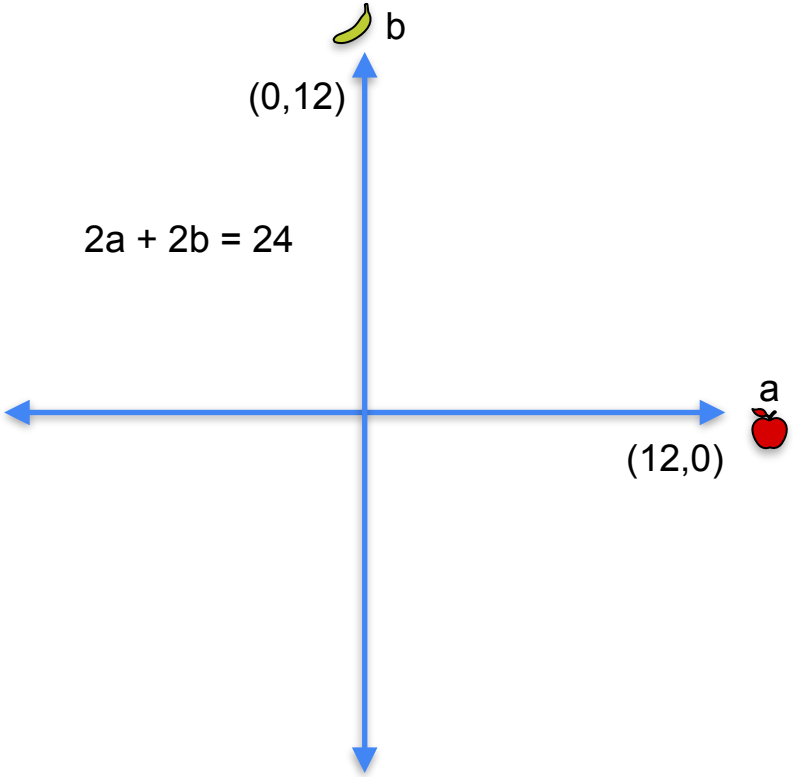

# Linear equation → line

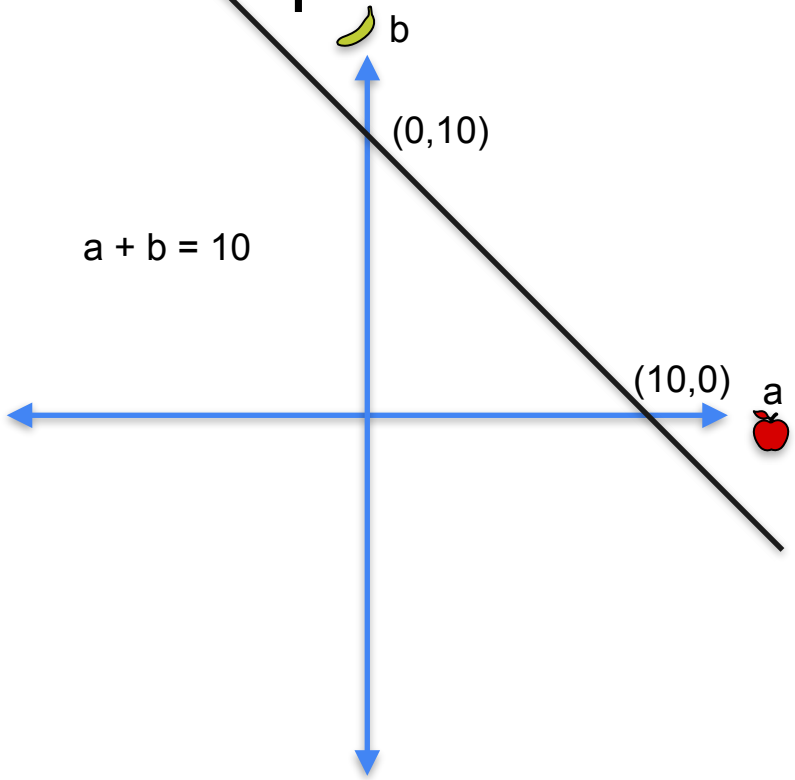


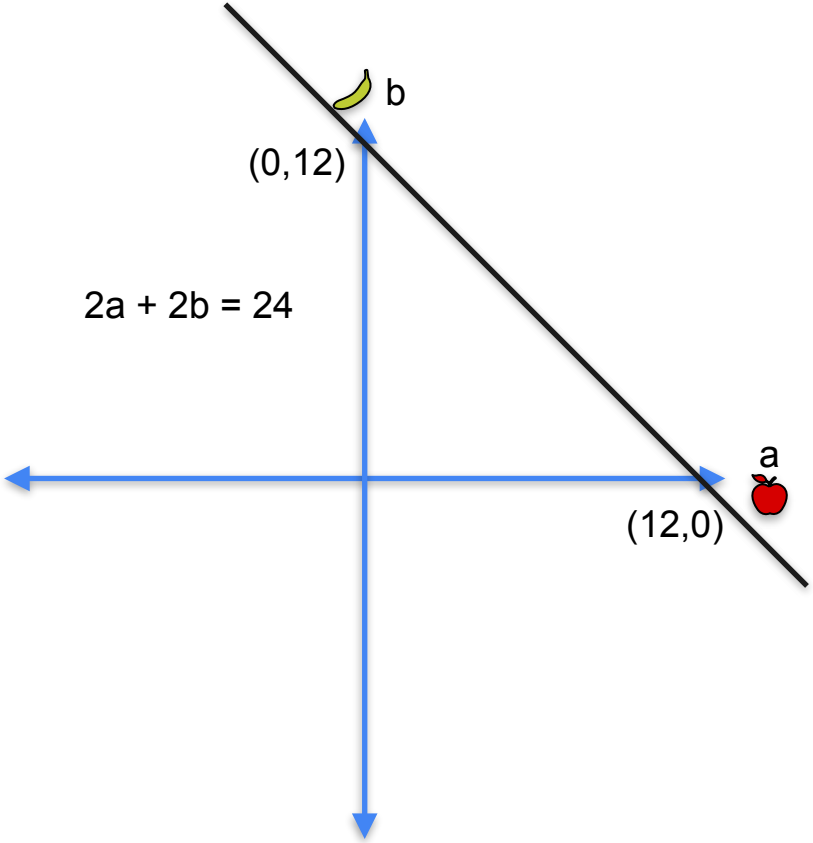

# Linear equation → line

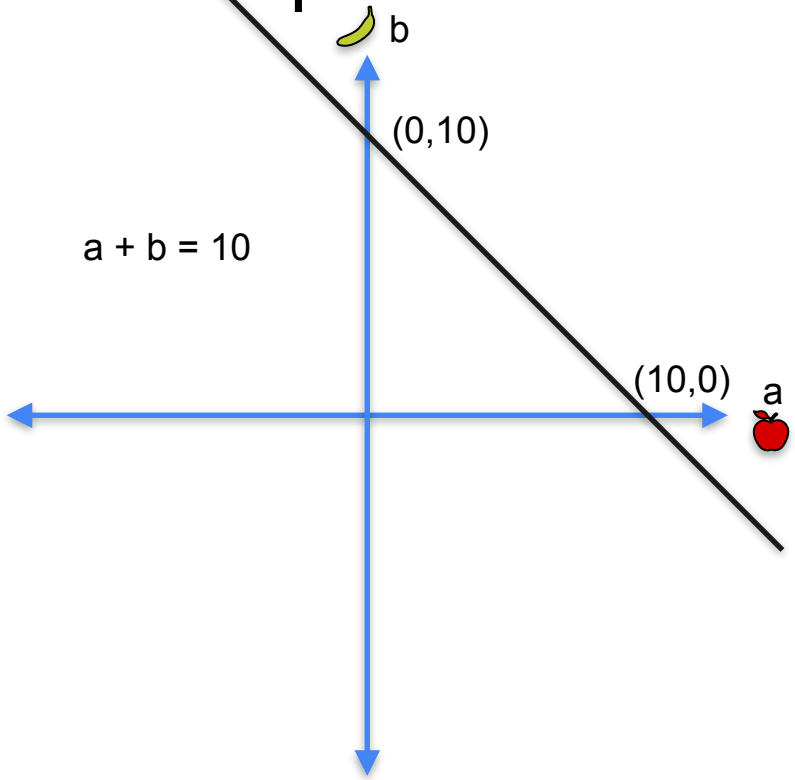


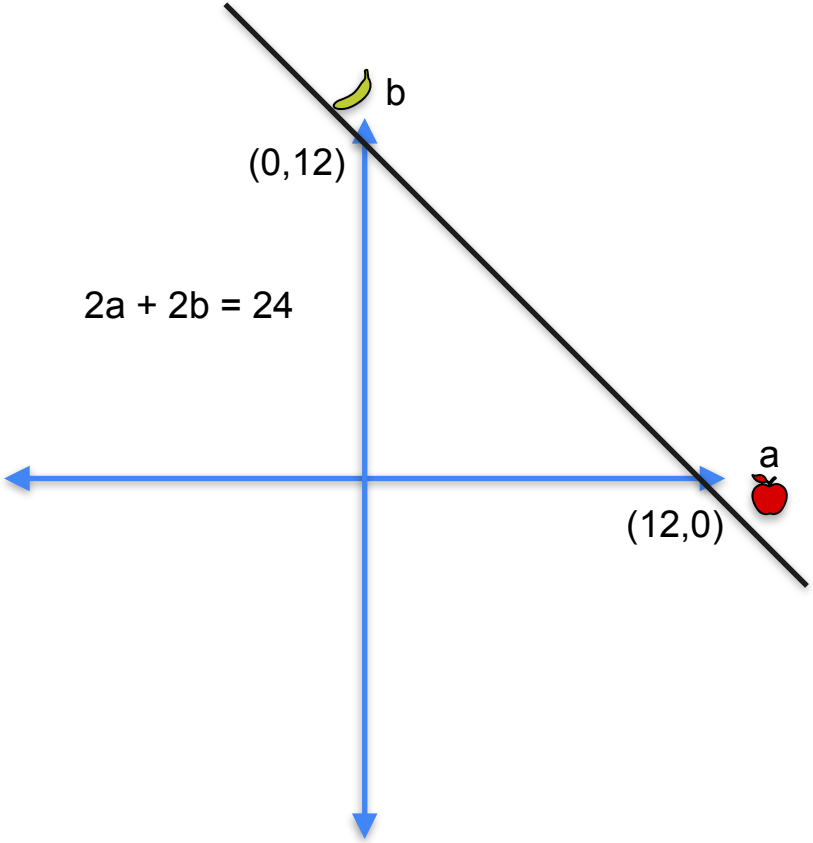

# Linear equation → line

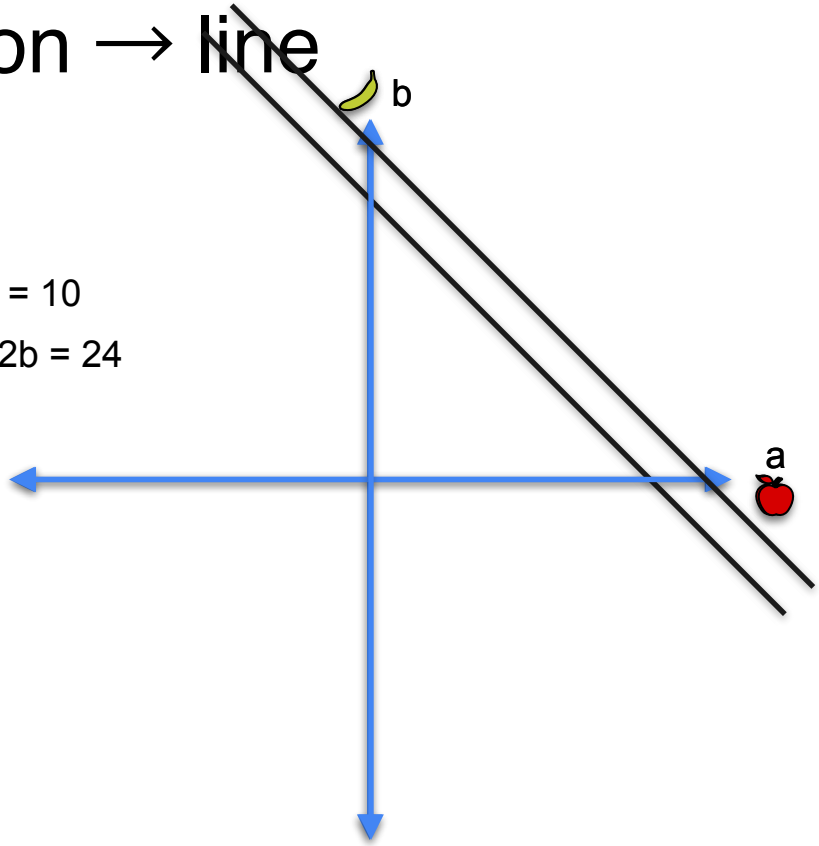

$a + b = 10$

$2a + 2b = 24$

# Linear equation → line

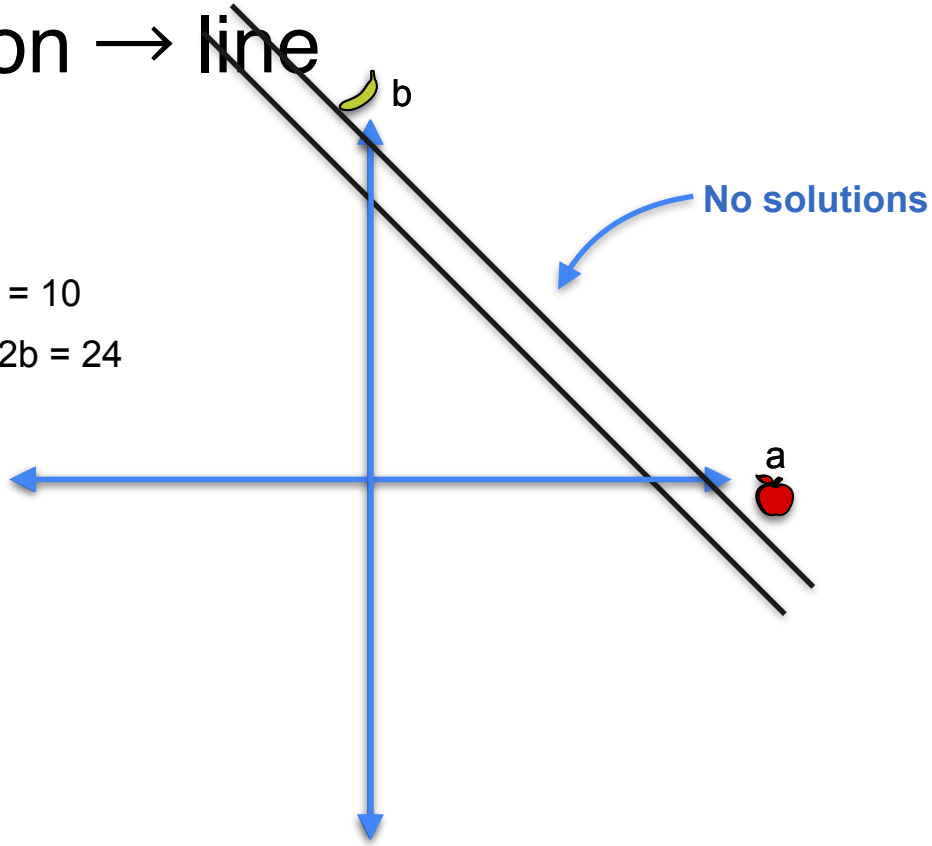

$a + b = 10$

$2a + 2b = 24$

# Systems of equations as lines

# Systems of equations as lines

**System 1**

- $a + b = 10$
- $a + 2b = 12$

# Systems of equations as lines

**System 1**

- $a + b = 10$
- $a + 2b = 12$

**System 2**

- $a + b = 10$
- $2a + 2b = 20$

# Systems of equations as lines

**System 1**

- $a + b = 10$
- $a + 2b = 12$

**System 2**

- $a + b = 10$
- $2a + 2b = 20$

**System 3**

- $a + b = 10$
- $2a + 2b = 24$

# Systems of equations as lines

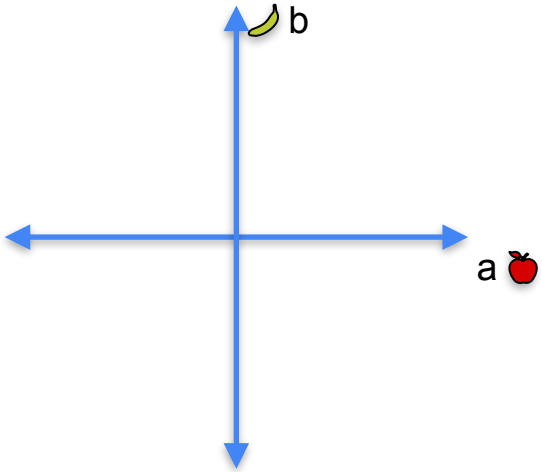

**System 1**

- $a + b = 10$
- $a + 2b = 12$

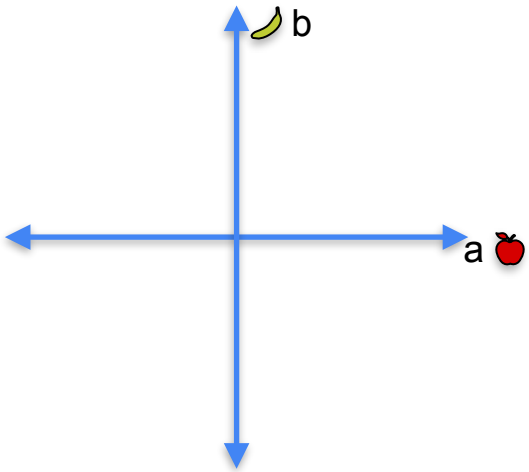

**System 2**

- $a + b = 10$
- $2a + 2b = 20$

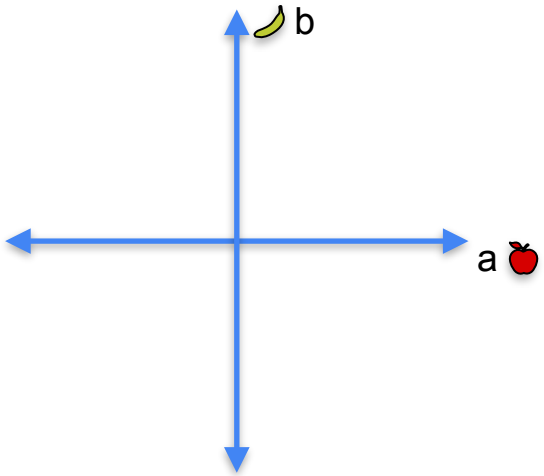

**System 3**

- $a + b = 10$
- $2a + 2b = 24$

# Systems of equations as lines

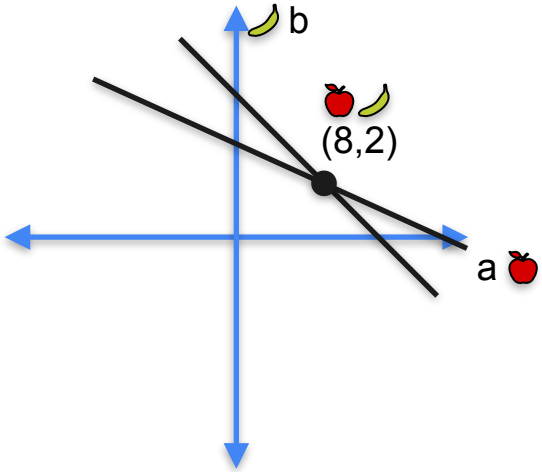

**System 1**

- a + b = 10
- a + 2b = 12

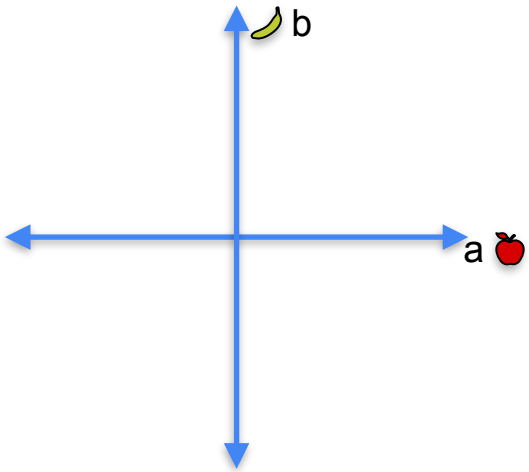

**System 2**

- a + b = 10
- 2a + 2b = 20

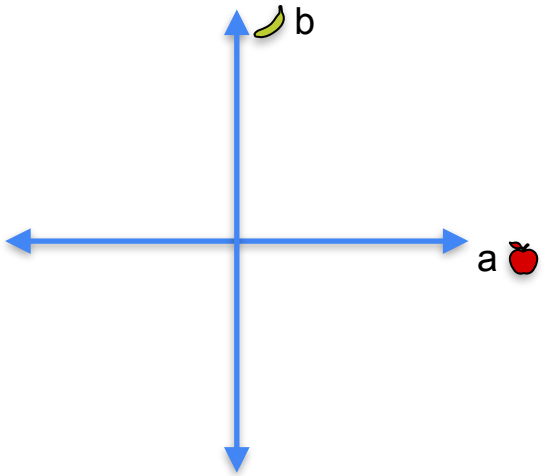

**System 3**

- a + b = 10
- 2a + 2b = 24

# Systems of equations as lines

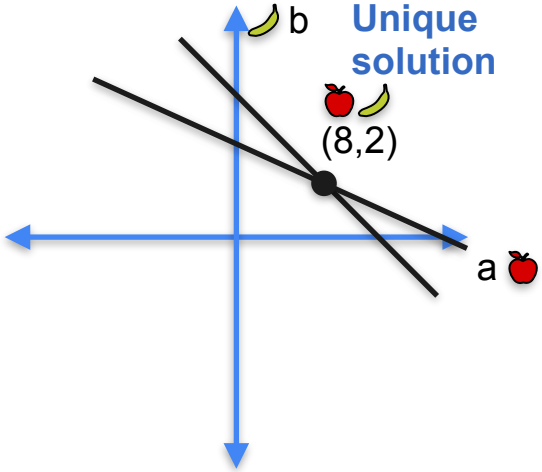

**System 1**

- a + b = 10
- a + 2b = 12

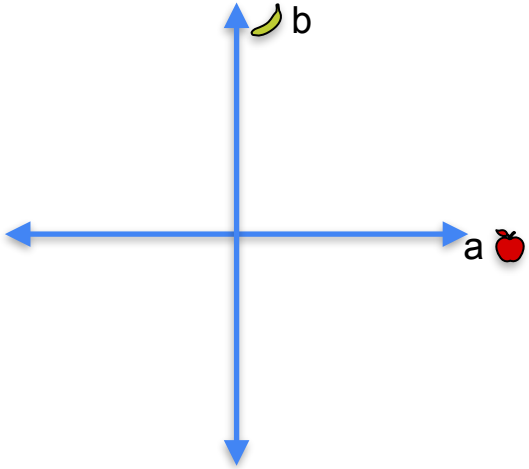

**System 2**

- a + b = 10
- 2a + 2b = 20

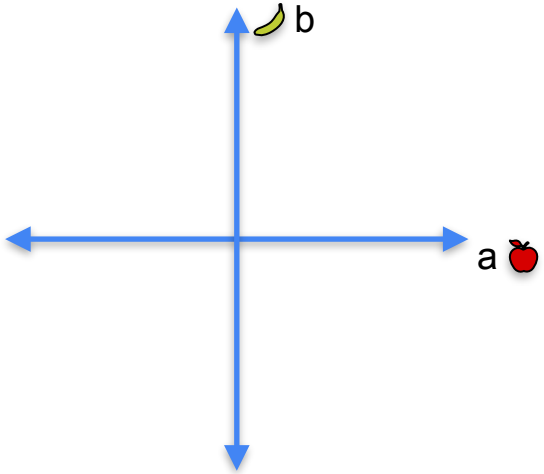

**System 3**

- a + b = 10
- 2a + 2b = 24

# Systems of equations as lines

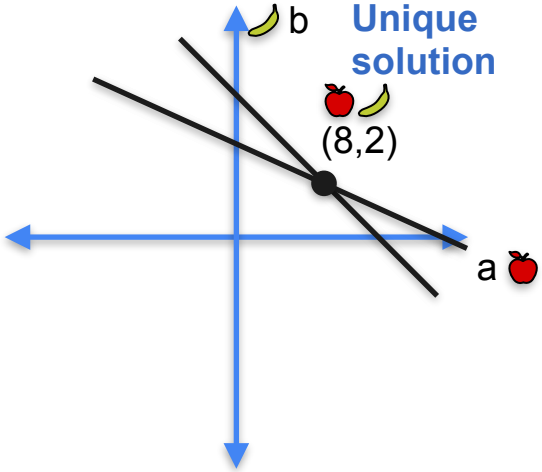

**System 1**

- a + b = 10
- a + 2b = 12

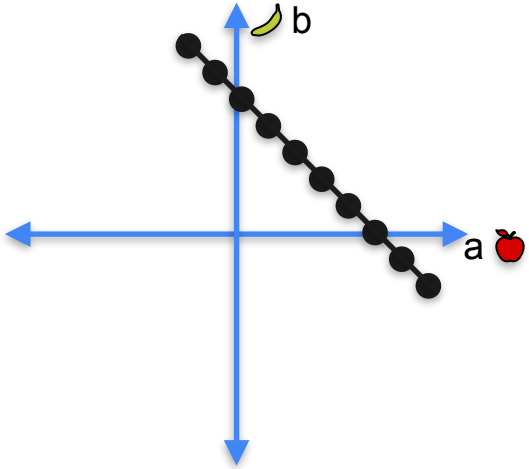

**System 2**

- a + b = 10
- 2a + 2b = 20

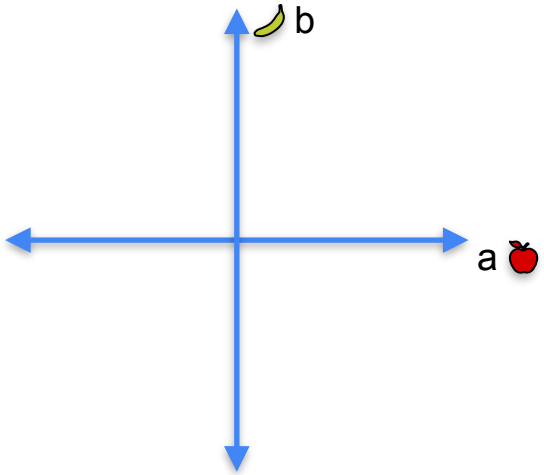

**System 3**

- a + b = 10
- 2a + 2b = 24

# Systems of equations as lines

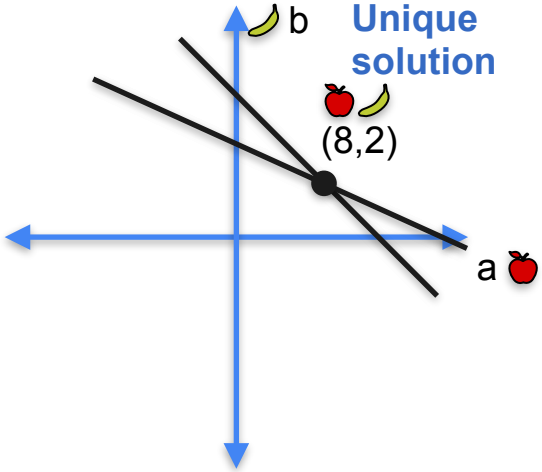

**System 1**

- a + b = 10
- a + 2b = 12

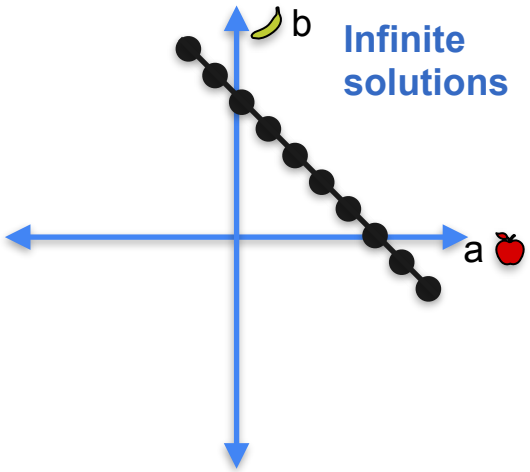

**System 2**

- a + b = 10
- 2a + 2b = 20

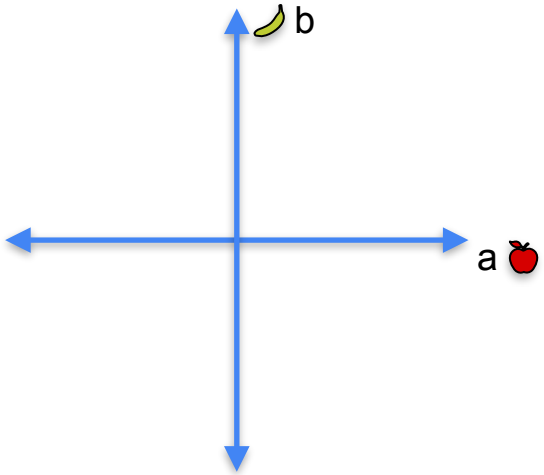

**System 3**

- a + b = 10
- 2a + 2b = 24

# Systems of equations as lines

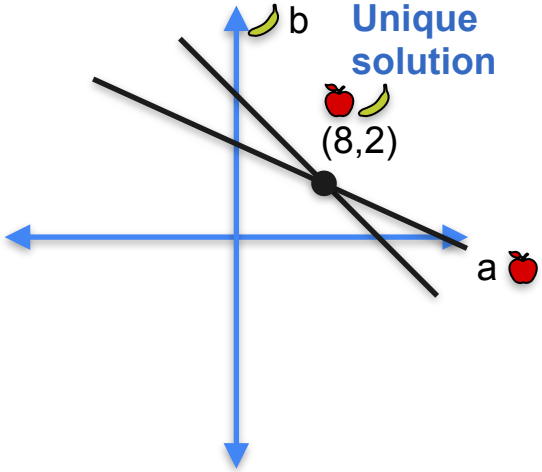

**System 1**

- a + b = 10
- a + 2b = 12

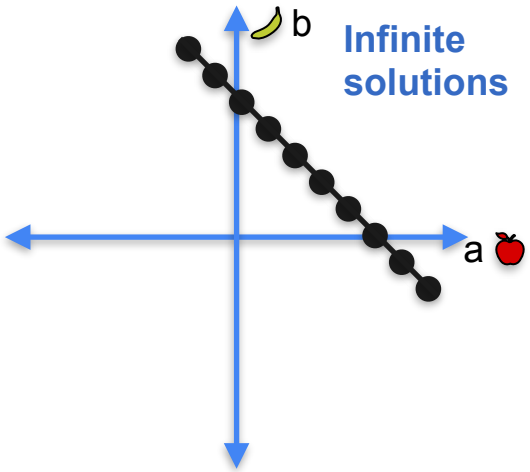

**System 2**

- a + b = 10
- 2a + 2b = 20

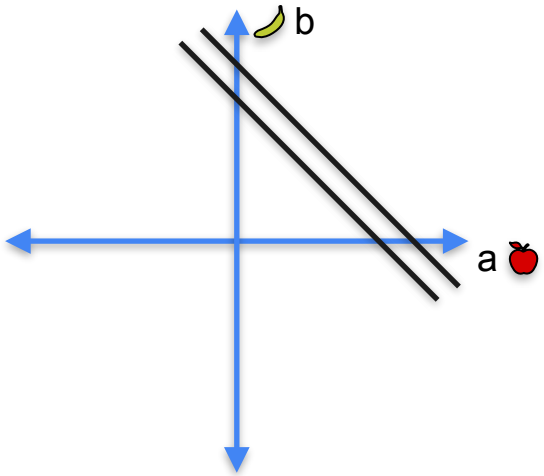

**System 3**

- a + b = 10
- 2a + 2b = 24

# Systems of equations as lines

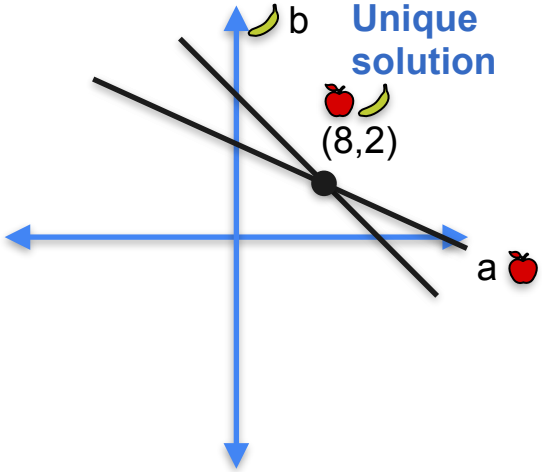

**System 1**

- a + b = 10
- a + 2b = 12

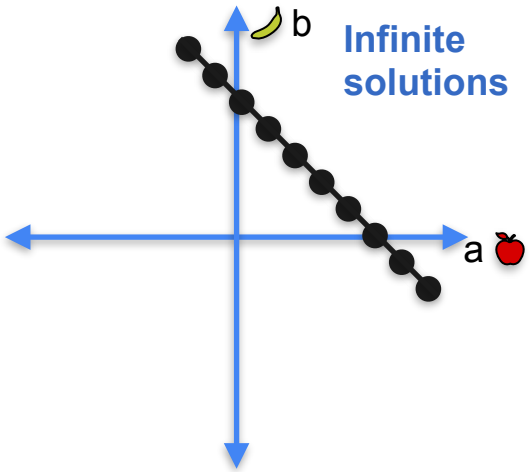

**System 2**

- a + b = 10
- 2a + 2b = 20

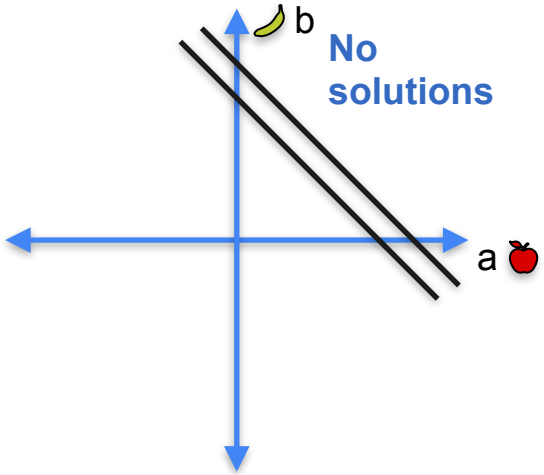

**System 3**

- a + b = 10
- 2a + 2b = 24

# Systems of equations as lines

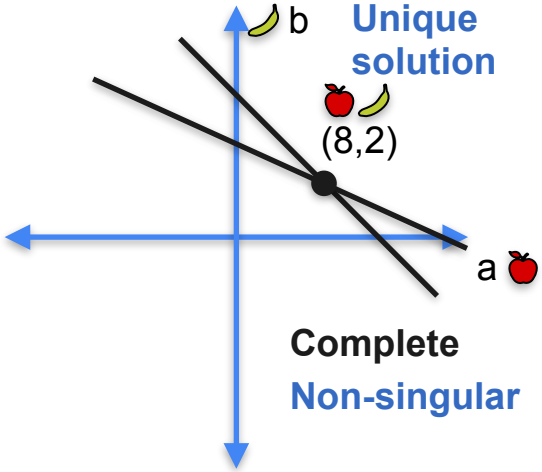

**System 1**

- a + b = 10
- a + 2b = 12

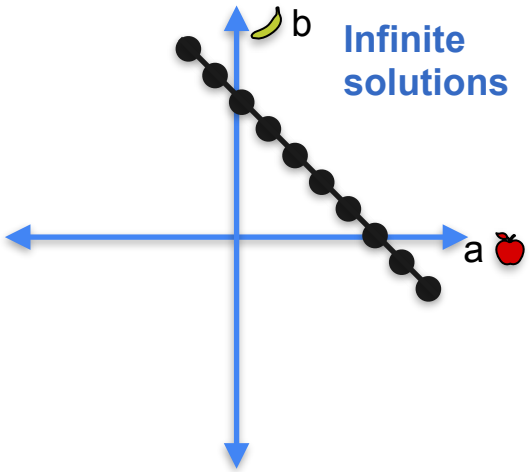

**System 2**

- a + b = 10
- 2a + 2b = 20

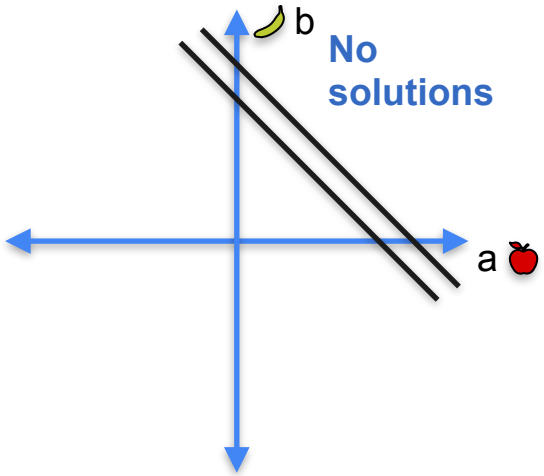

**System 3**

- a + b = 10
- 2a + 2b = 24

# Systems of equations as lines

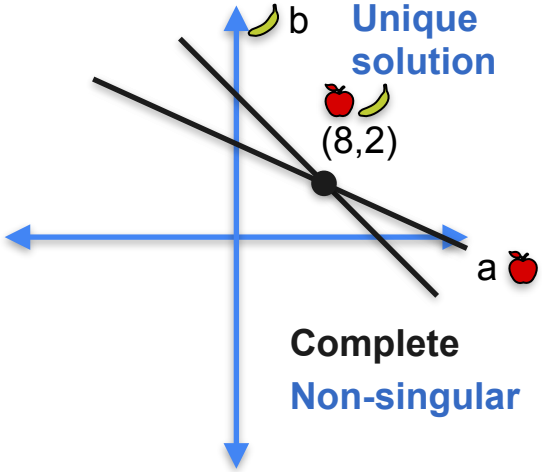

**System 1**

- a + b = 10
- a + 2b = 12

**Complete**

**Non-singular**

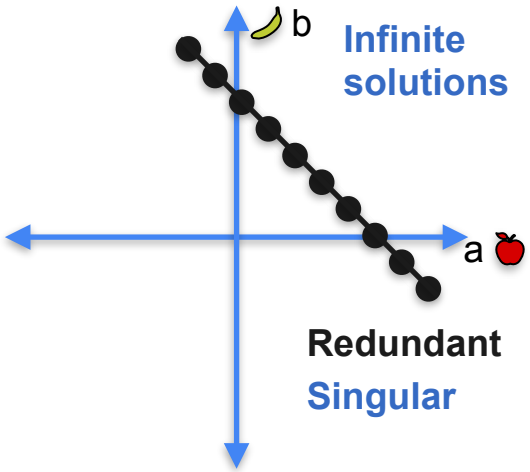

**System 2**

- a + b = 10
- 2a + 2b = 20

**Redundant**

**Singular**

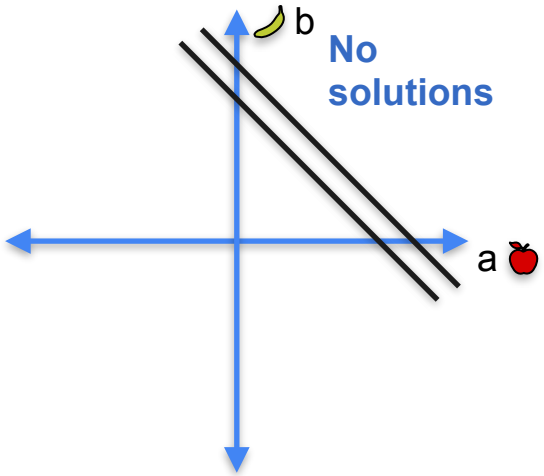

**System 3**

- a + b = 10
- 2a + 2b = 24

# Systems of equations as lines

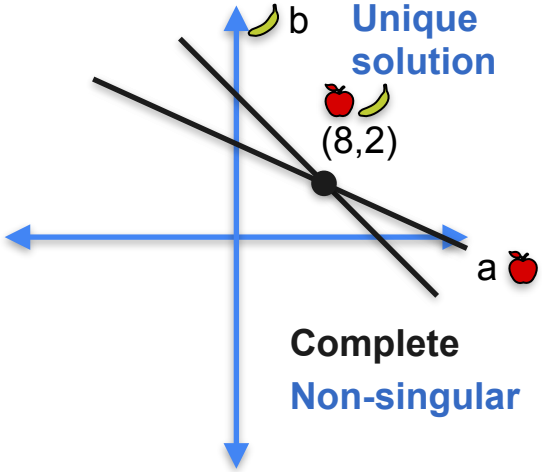

**System 1**

- a + b = 10
- a + 2b = 12

**Complete**

**Non-singular**

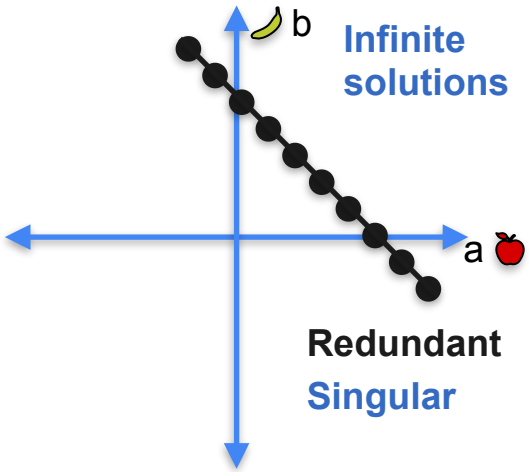

**System 2**

- a + b = 10
- 2a + 2b = 20

**Redundant**

**Singular**

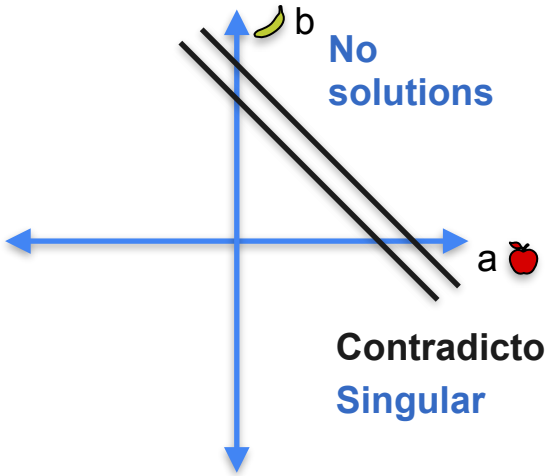

**System 3**

- a + b = 10
- 2a + 2b = 24

**Contradictory**

**Singular**

# Quiz

**Problem 1**

Which of the following plots corresponds to the system of equations:

- $3a + 2b = 8$
- $2a - b = 3$

a)

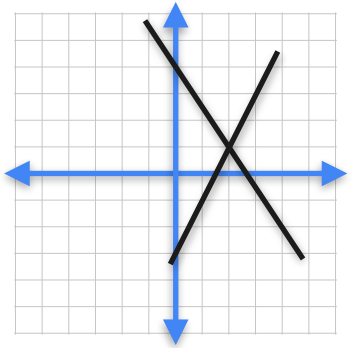

b)

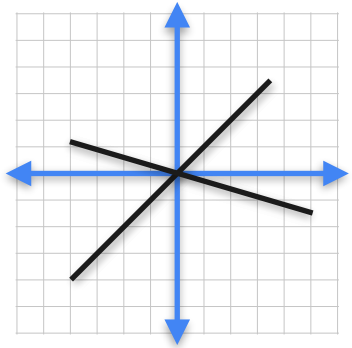

c)

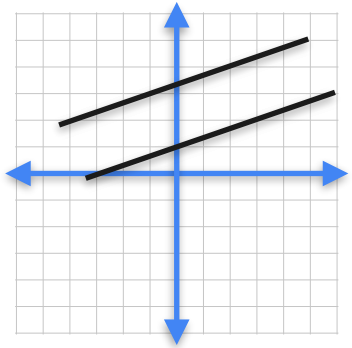

d)

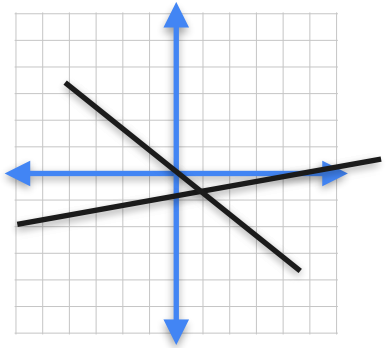

**Problem 2**

Is this system singular or non-singular?

# Solution

## Problem 1

a)

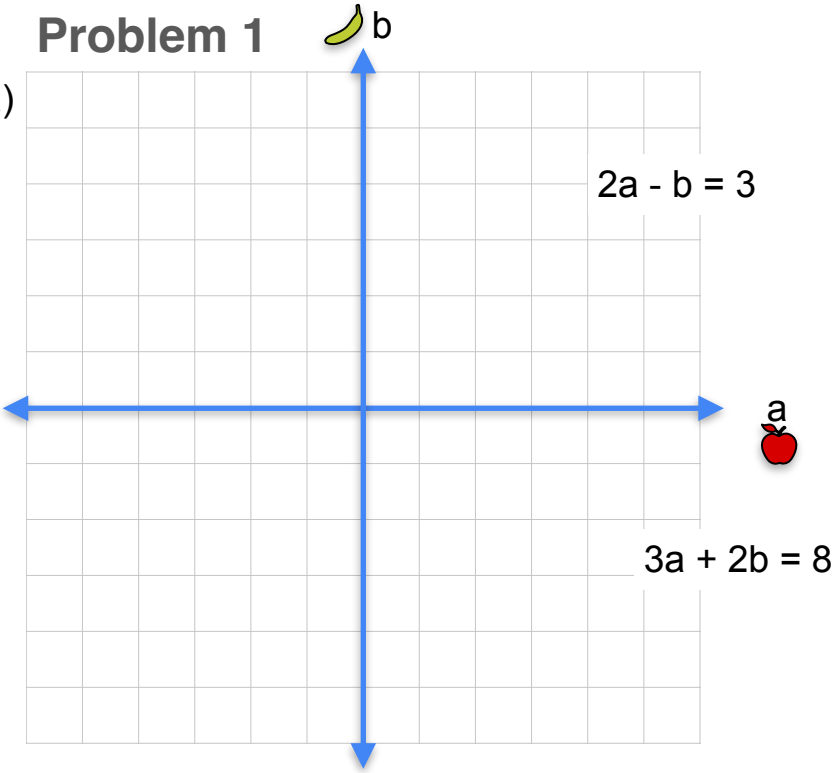


## Problem 2

Since the lines cross at a unique point, the system is non-singular.

# Solution

## Problem 1

a)

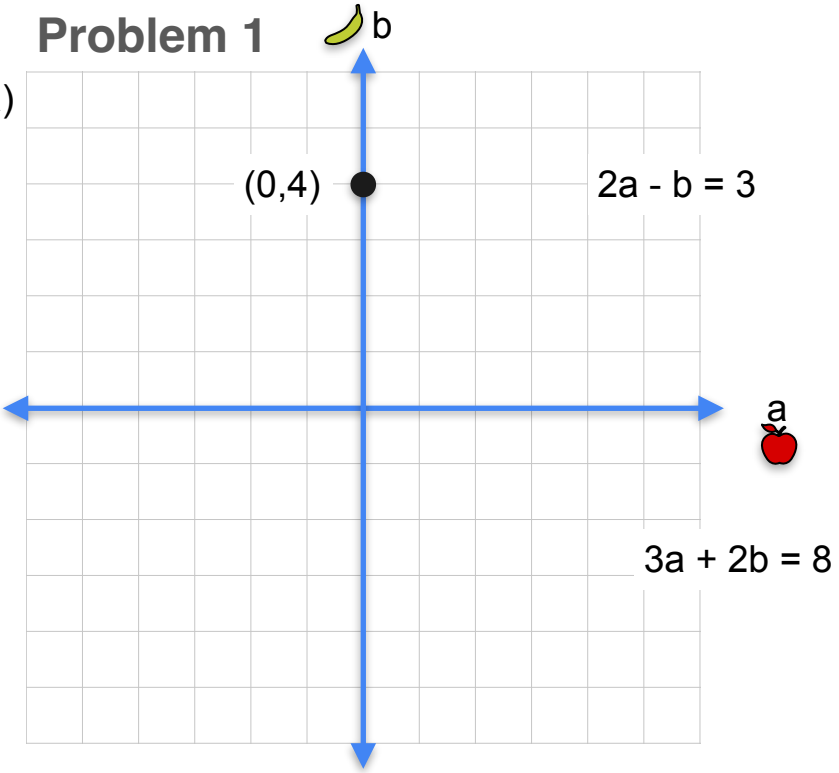


## Problem 2

Since the lines cross at a unique point, the system is non-singular.

# Solution

## Problem 1

a)

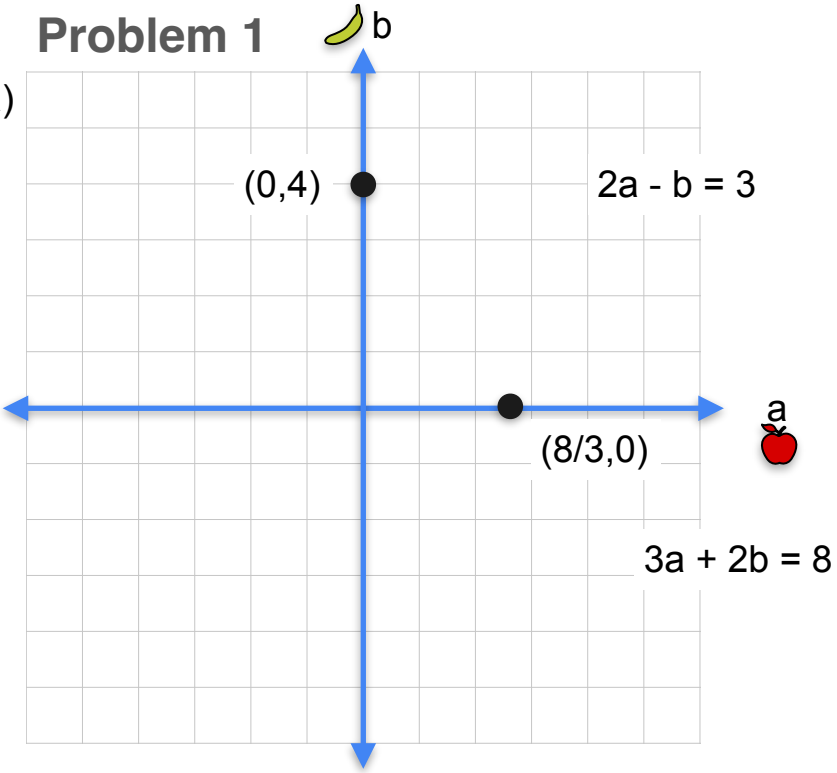


## Problem 2

Since the lines cross at a unique point, the system is non-singular.

# Solution

## Problem 1

a)

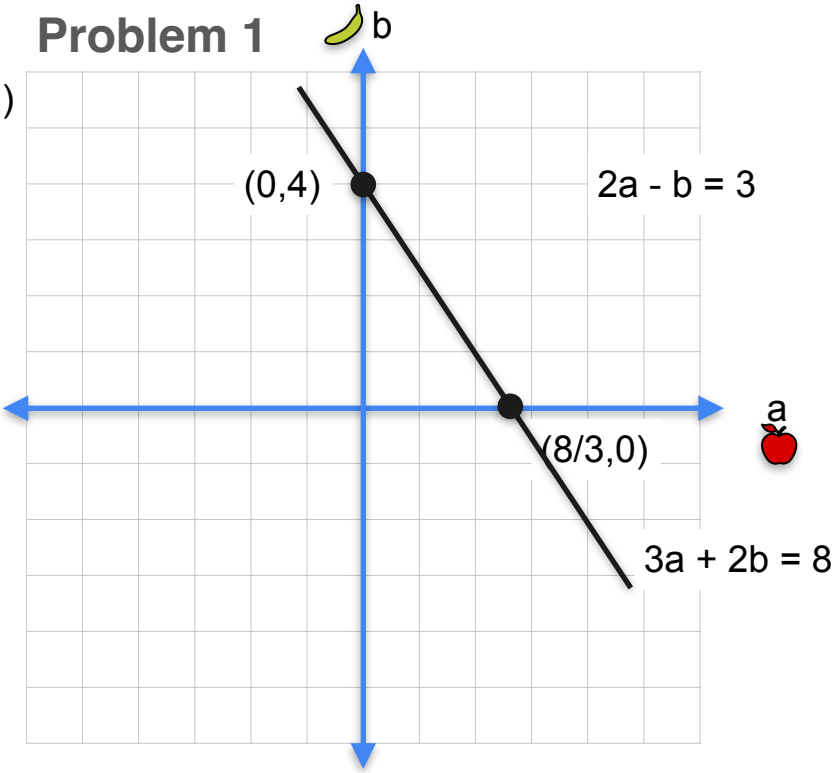


## Problem 2

Since the lines cross at a unique point, the system is non-singular.

# Solution

## Problem 1

a)

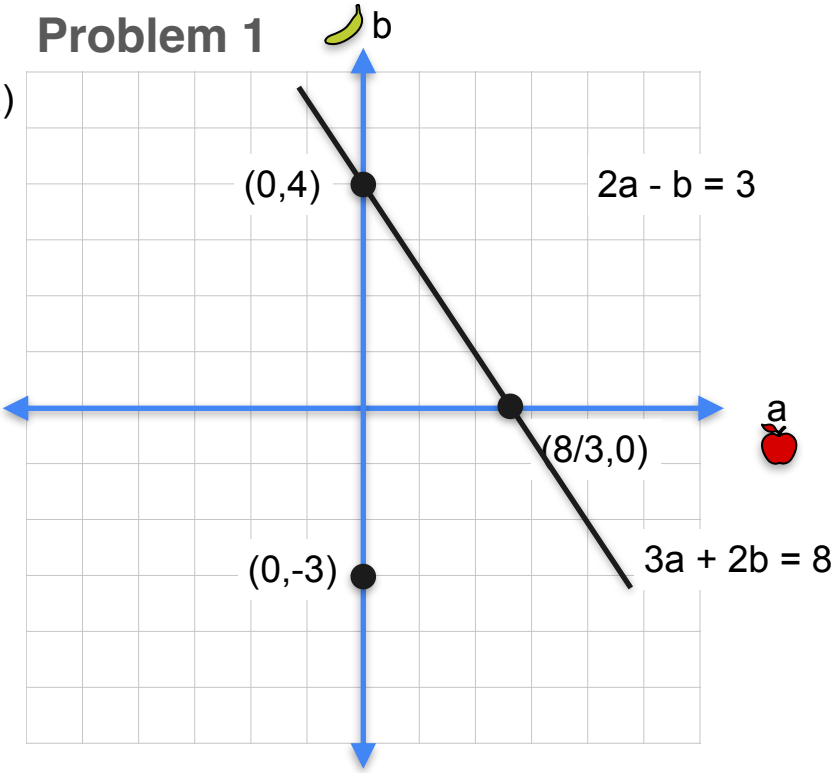


## Problem 2

Since the lines cross at a unique point, the system is non-singular.

# Solution

## Problem 1

a)

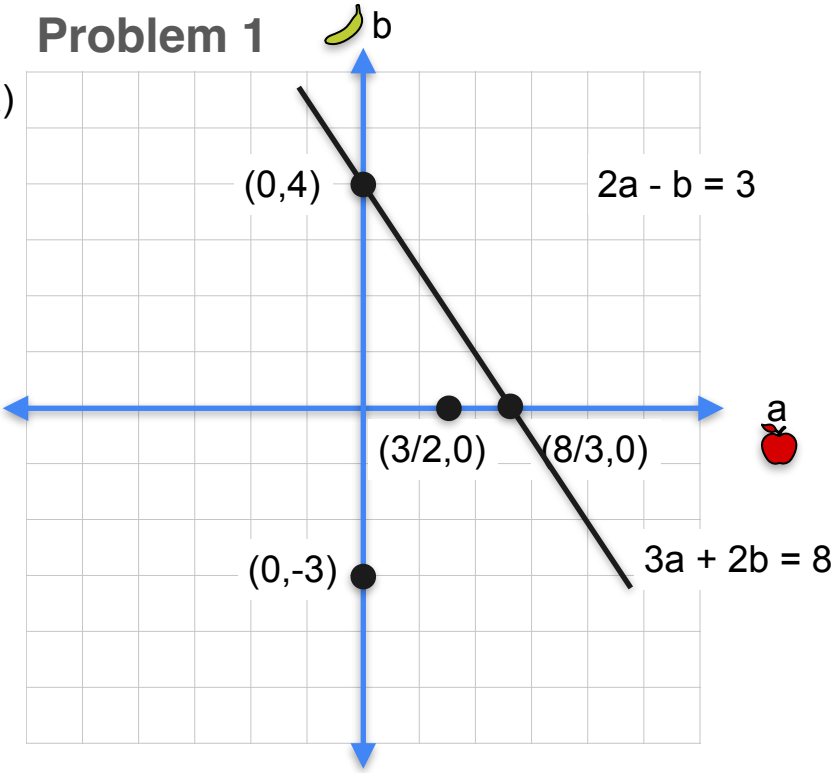


## Problem 2

Since the lines cross at a unique point, the system is non-singular.

# Solution

## Problem 1

a)

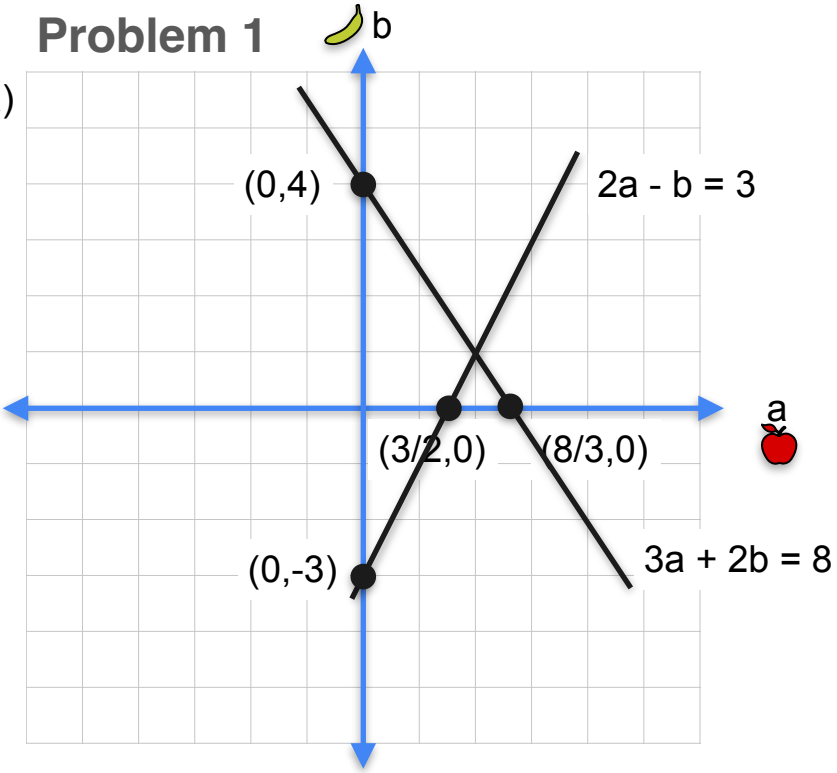


## Problem 2

Since the lines cross at a unique point, the system is non-singular.

# Solution

## Problem 1

a)

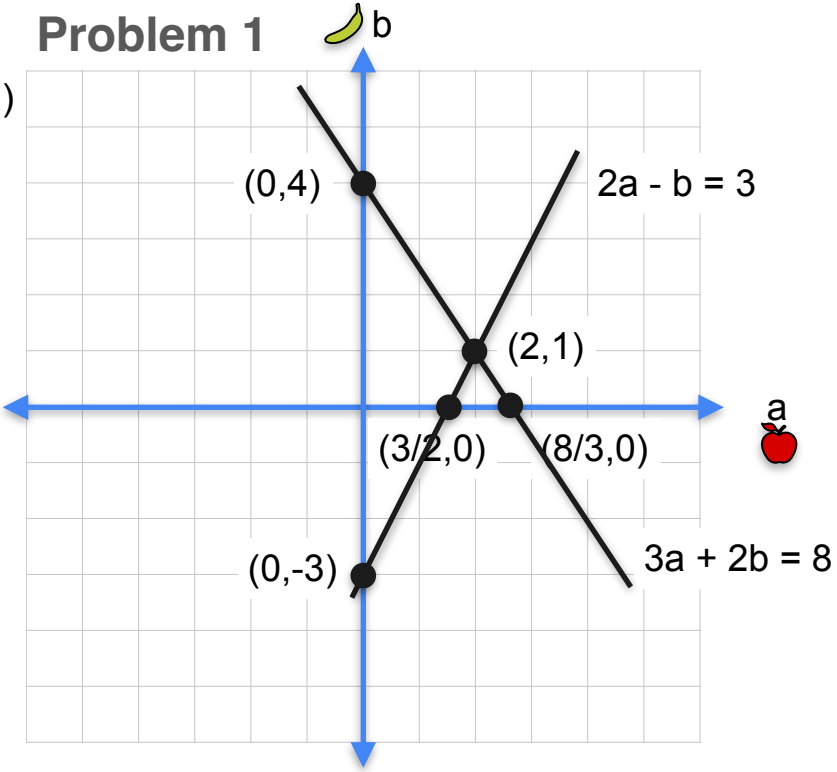


## Problem 2

Since the lines cross at a unique point, the system is non-singular.

DeepLearning.AI

# System of Linear Equations

## A geometric notion of singularity

# Systems of equations as lines

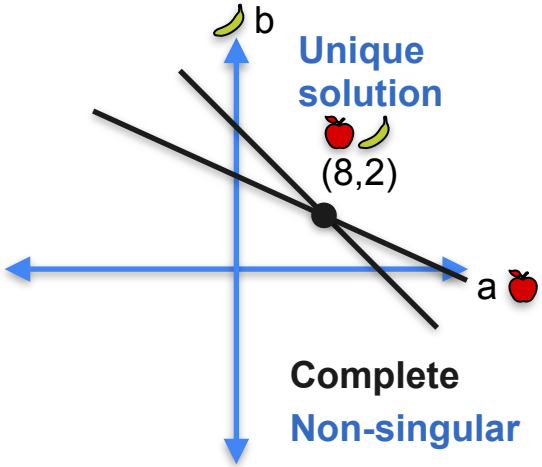

**System 1**

- a + b = 10
- a + 2b = 12

**Complete**

**Non-singular**

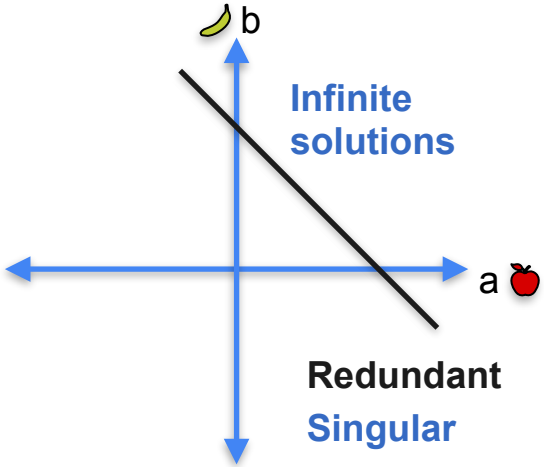

**System 2**

- a + b = 10
- 2a + 2b = 20

**Redundant**

**Singular**

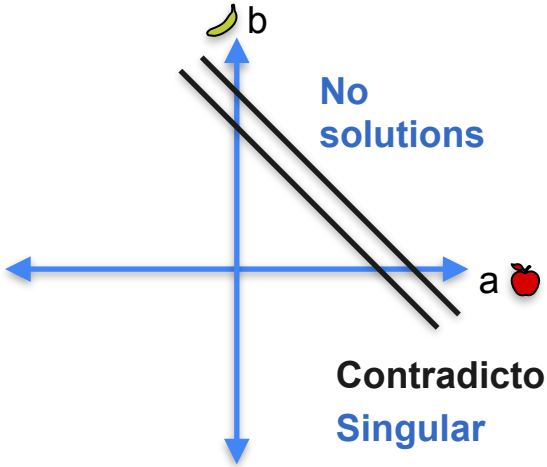

**System 3**

- a + b = 10
- 2a + 2b = 24

**Contradictory**

**Singular**

# Systems of equations as lines

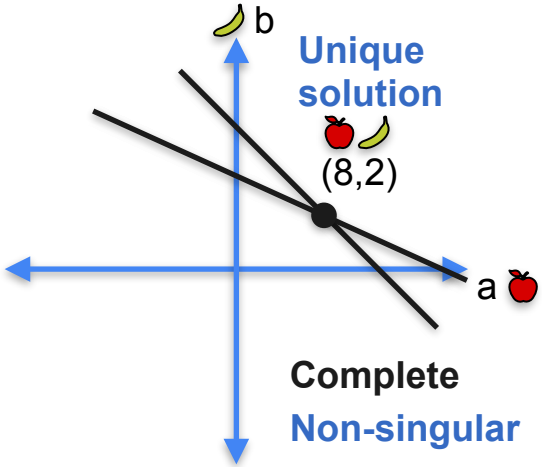

**System 1**

- a + b = 10
- a + 2b = 12

**Complete**

**Non-singular**

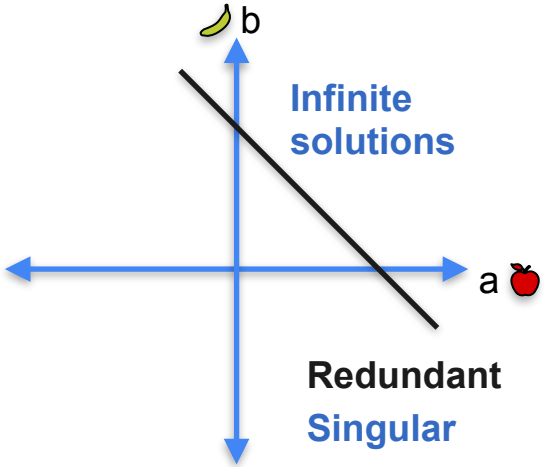

**System 2**

- a + b = 10
- 2a + 2b = 20

**Redundant**

**Singular**

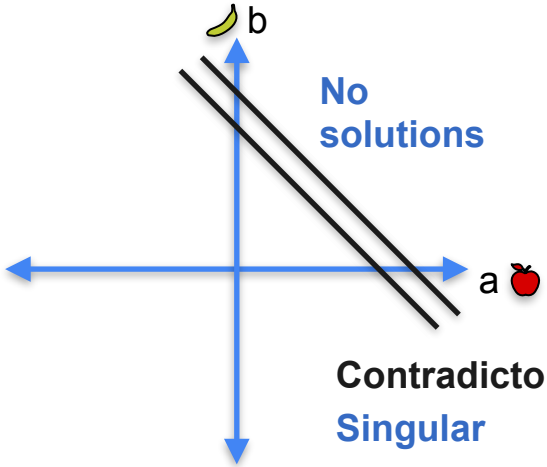

**System 3**

- a + b = 10
- 2a + 2b = 24

**Contradictory**

**Singular**

# Systems of equations as lines

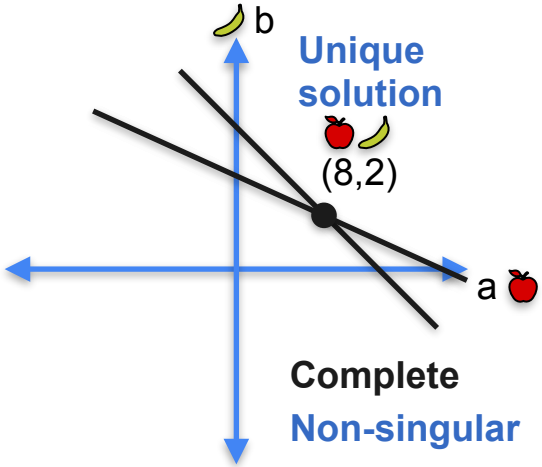

**System 1**

- a + b = 0
- a + 2b = 0

**Complete**

**Non-singular**

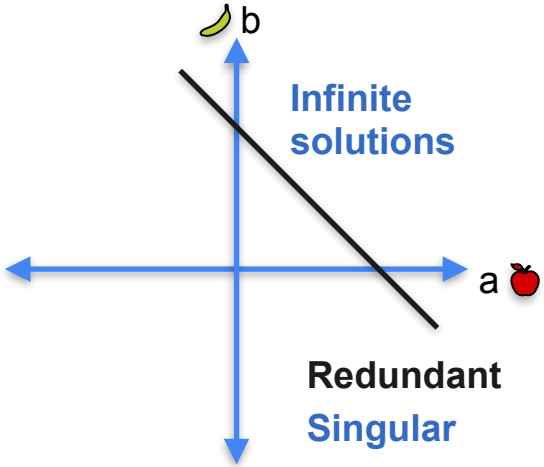

**System 2**

- a + b = 10
- 2a + 2b = 20

**Redundant**

**Singular**

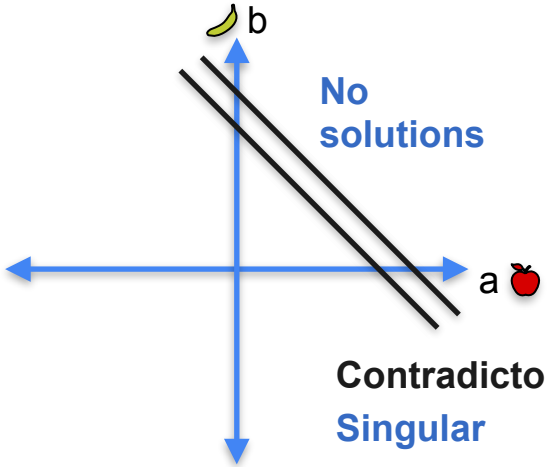

**System 3**

- a + b = 10
- 2a + 2b = 24

**Contradictory**

**Singular**

# Systems of equations as lines

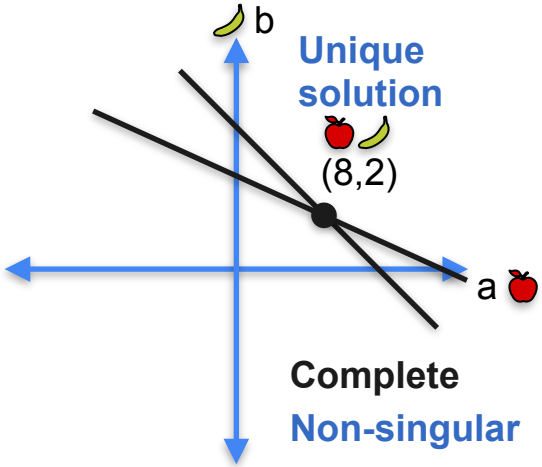

**System 1**

- a + b = 0
- a + 2b = 0

**Complete**

**Non-singular**

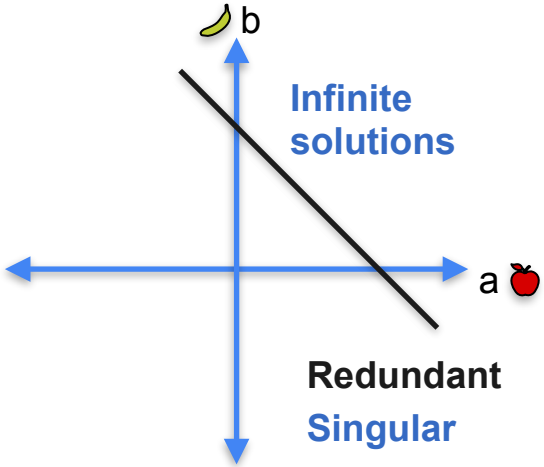

**System 2**

- a + b = 0
- 2a + 2b = 0

**Redundant**

**Singular**

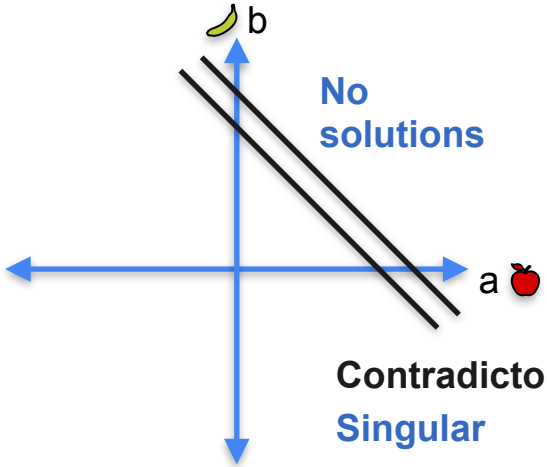

**System 3**

- a + b = 10
- 2a + 2b = 24

**Contradictory**

**Singular**

# Systems of equations as lines

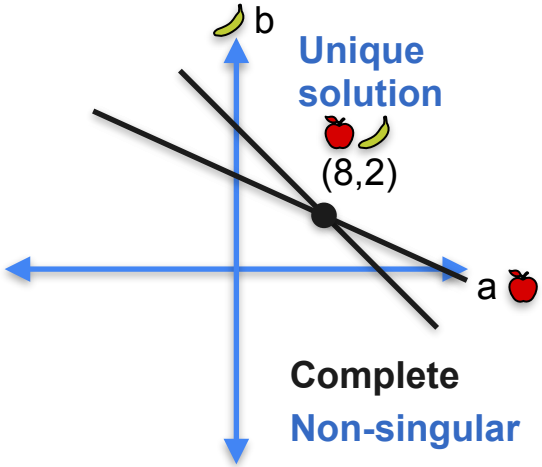

**System 1**

- a + b = 0
- a + 2b = 0

**Complete**

**Non-singular**

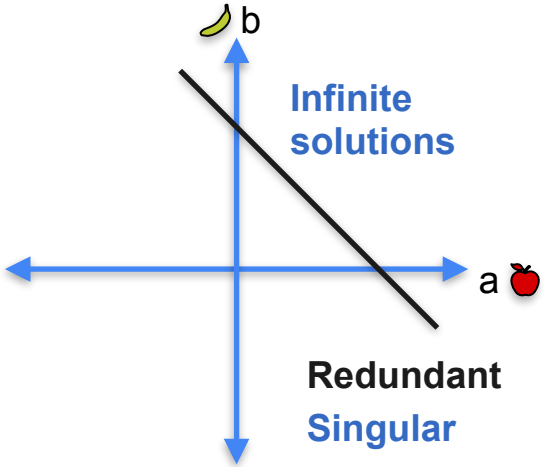

**System 2**

- a + b = 0
- 2a + 2b = 0

**Redundant**

**Singular**

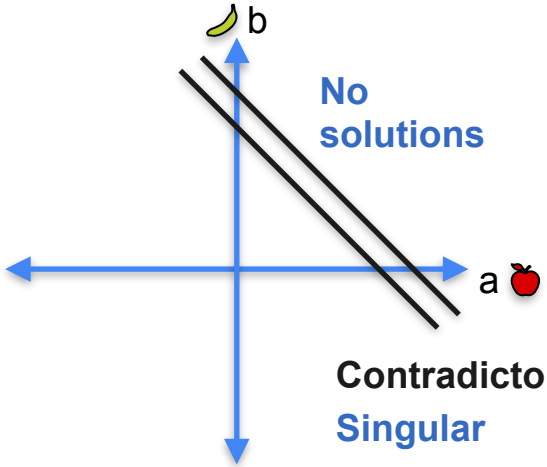

**System 3**

- a + b = 0
- 2a + 2b = 0

**Contradictory**

**Singular**

# Systems of equations as lines

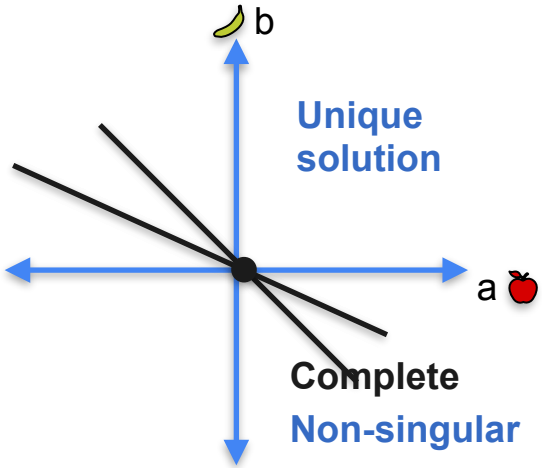

**System 1**

- a + b = 0
- a + 2b = 0

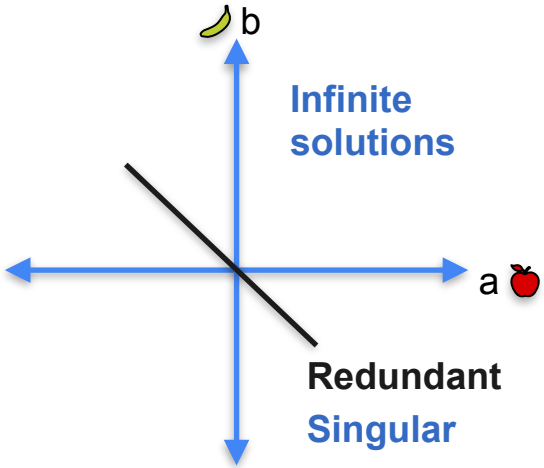

**System 2**

- a + b = 0
- 2a + 2b = 0

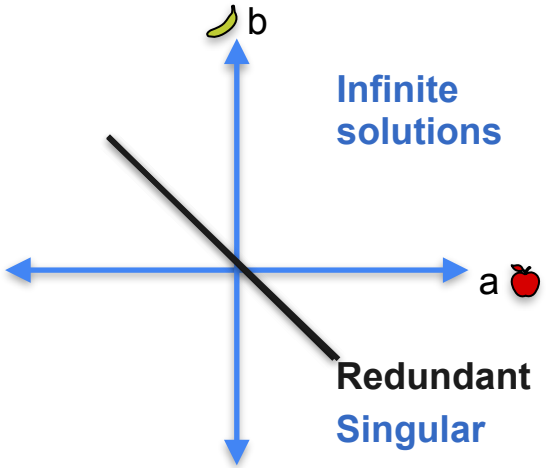

**System 3**

- a + b = 0
- 2a + 2b = 0

DeepLearning.AI

# System of Linear Equations

## Singular vs nonsingular matrices

# Systems of equations as matrices

**System 1**

- $a + b = 0$
- $a + 2b = 0$

**System 2**

- $a + b = 0$
- $2a + 2b = 0$

# Systems of equations as matrices

**System 1**

- $a + b = 0$
- $a + 2b = 0$

| | |
|---|---|
| 1 | 1 |
| 1 | 2 |

**System 2**

- $a + b = 0$
- $2a + 2b = 0$

# Systems of equations as matrices

**System 1**

- $a + b = 0$
- $a + 2b = 0$

| | |
|---|---|
| 1 | 1 |
| 1 | 2 |

**System 2**

- $a + b = 0$
- $2a + 2b = 0$

| | |
|---|---|
| 1 | 1 |
| 2 | 2 |

# Systems of equations as matrices

**System 1**

- a + b = 0
- a + 2b = 0

| | |
|---|---|
| 1 | 1 |
| 1 | 2 |

**Non-singular system**

**(Unique solution)**

**System 2**

- a + b = 0
- 2a + 2b = 0

| | |
|---|---|
| 1 | 1 |
| 2 | 2 |

# Systems of equations as matrices

**System 1**

- a + b = 0
- a + 2b = 0

| | |
|---|---|
| 1 | 1 |
| 1 | 2 |

**Non-singular system**

**Non-singular matrix**

**(Unique solution)**

**System 2**

- a + b = 0
- 2a + 2b = 0

| | |
|---|---|
| 1 | 1 |
| 2 | 2 |

# Systems of equations as matrices

**System 1**

- a + b = 0
- a + 2b = 0

| | |
|---|---|
| 1 | 1 |
| 1 | 2 |

**Non-singular system**

**Non-singular matrix**

**(Unique solution)**

**System 2**

- a + b = 0
- 2a + 2b = 0

| | |
|---|---|
| 1 | 1 |
| 2 | 2 |

**Singular system**

**(Infinitely many solutions)**

# Systems of equations as matrices

**System 1**

- a + b = 0
- a + 2b = 0

| | |
|---|---|
| 1 | 1 |
| 1 | 2 |

**Non-singular system**

**Non-singular matrix**

**(Unique solution)**

**System 2**

- a + b = 0
- 2a + 2b = 0

| | |
|---|---|
| 1 | 1 |
| 2 | 2 |

**Singular system**

**Singular matrix**

**(Infinitely many solutions)**

DeepLearning.AI

# System of Linear Equations

## Linear dependence and independence

# Linear dependence between rows

**Non-singular**

- a + b = 0
- a + 2b = 0

| | |
|---|---|
| 1 | 1 |
| 1 | 2 |

**Singular system**

- a + b = 0
- 2a + 2b = 0

| | |
|---|---|
| 1 | 1 |
| 2 | 2 |

# Linear dependence between rows

**Non-singular**

- a + b = 0
- a + 2b = 0

| | |
|---|---|
| 1 | 1 |
| 1 | 2 |

**Singular system**

- a + b = 0
- 2a + 2b = 0

| | |
|---|---|
| 1 | 1 |
| 2 | 2 |

**Second equation is a multiple of the first one**

# Linear dependence between rows

**Non-singular**

- $a + b = 0$
- $a + 2b = 0$

| | |
|---|---|
| 1 | 1 |
| 1 | 2 |

**Singular system**

- $a + b = 0$
- $2a + 2b = 0$

| | |
|---|---|
| 1 | 1 |
| 2 | 2 |

**Second equation is a multiple of the first one**

**Second row is a multiple of the first row**

# Linear dependence between rows

**Non-singular**

- $a + b = 0$
- $a + 2b = 0$

| | |
|---|---|
| 1 | 1 |
| 1 | 2 |

**Singular system**

- $a + b = 0$
- $2a + 2b = 0$

| | |
|---|---|
| 1 | 1 |
| 2 | 2 |

**Second equation is a multiple of the first one**

**Second row is a multiple of the first row**

**Rows are *linearly dependent***

# Linear dependence between rows

**Non-singular**

- a + b = 0
- a + 2b = 0

| | |
|---|---|
| 1 | 1 |
| 1 | 2 |

**No equation is a multiple of the other one**

**Singular system**

- a + b = 0
- 2a + 2b = 0

| | |
|---|---|
| 1 | 1 |
| 2 | 2 |

**Second equation is a multiple of the first one**

**Second row is a multiple of the first row**

**Rows are *linearly dependent***

# Linear dependence between rows

**Non-singular**

- a + b = 0
- a + 2b = 0

| | |
|---|---|
| 1 | 1 |
| 1 | 2 |

**No equation is a multiple of the other one**

**No row is a multiple of the other one**

**Singular system**

- a + b = 0
- 2a + 2b = 0

| | |
|---|---|
| 1 | 1 |
| 2 | 2 |

**Second equation is a multiple of the first one**

**Second row is a multiple of the first row**

**Rows are *linearly dependent***

# Linear dependence between rows

**Non-singular**

- a + b = 0
- a + 2b = 0

| | |
|---|---|
| 1 | 1 |
| 1 | 2 |

**No equation is a multiple of the other one**

**No row is a multiple of the other one**

**Rows are *linearly independent***

**Singular system**

- a + b = 0
- 2a + 2b = 0

| | |
|---|---|
| 1 | 1 |
| 2 | 2 |

**Second equation is a multiple of the first one**

**Second row is a multiple of the first row**

**Rows are *linearly dependent***

DeepLearning.AI

# System of Linear Equations

## The determinant

# Linear dependence between rows

**Non-singular matrix**

| | |
|---|---|
| 1 | 1 |
| 1 | 2 |

**Singular matrix**

| | |
|---|---|
| 1 | 1 |
| 2 | 2 |

# Linear dependence between rows

**Non-singular matrix**

| | |
|---|---|
| 1 | 1 |
| 1 | 2 |

**Singular matrix**

| | |
|---|---|
| 1 | 1 |
| 2 | 2 |

# Linear dependence between rows

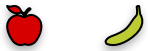

**Non-singular matrix**

| | |
|---|---|
| 1 | 1 |
| 1 | 2 |

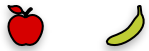

**Singular matrix**

| | |
|---|---|
| 1 | 1 |
| 2 | 2 |

| | |
|---|---|
| 1 | 1 |

# Linear dependence between rows

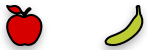

**Non-singular matrix**

| | |
|---|---|
| 1 | 1 |
| 1 | 2 |

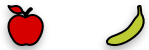

**Singular matrix**

| | |
|---|---|
| 1 | 1 |
| 2 | 2 |

| | | | |
|---|---|---|---|
| 1 | 1 | x 2 | = |

# Linear dependence between rows

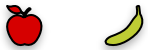

**Non-singular matrix**

| | |
|---|---|
| 1 | 1 |
| 1 | 2 |

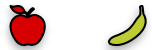

**Singular matrix**

| | |
|---|---|
| 1 | 1 |
| 2 | 2 |

| | | | | | |
|---|---|---|---|---|---|
| 1 | 1 | x 2 | = | 2 | 2 |

# Linear dependence between rows

**Non-singular matrix**

| | |
|---|---|
| 1 | 1 |
| 1 | 2 |

**Singular matrix**

| | |
|---|---|
| 1 | 1 |
| 2 | 2 |

| | | | | | |
|---|---|---|---|---|---|
| 1 | 1 | x 2 | = | 2 | 2 |

**Rows linearly dependent**

# Linear dependence between rows

**Non-singular matrix**

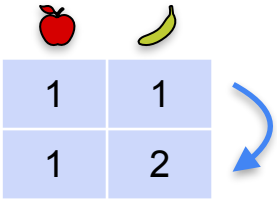


**Singular matrix**

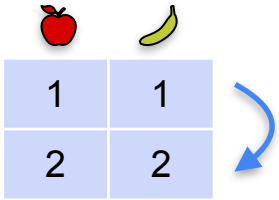


| | | | | | |
|---|---|---|---|---|---|
| 1 | 1 | x 2 | = | 2 | 2 |

**Rows linearly dependent**

# Linear dependence between rows

**Non-singular matrix**

| | |
|---|---|
| 1 | 1 |
| 1 | 2 |

| | |
|---|---|
| 1 | 1 |

**Singular matrix**

| | |
|---|---|
| 1 | 1 |
| 2 | 2 |

| | | | | | |
|---|---|---|---|---|---|
| 1 | 1 | x 2 | = | 2 | 2 |

**Rows linearly dependent**

# Linear dependence between rows

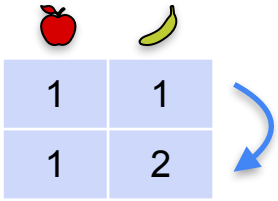

**Non-singular matrix**

| | |
|---|---|
| 1 | 1 |
| 1 | 2 |

| | | | |
|---|---|---|---|
| 1 | 1 | x ? | = |

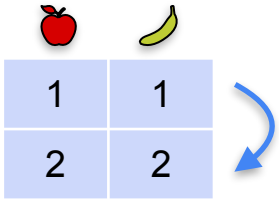

**Singular matrix**

| | |
|---|---|
| 1 | 1 |
| 2 | 2 |

| | | | | | |
|---|---|---|---|---|---|
| 1 | 1 | x 2 | = | 2 | 2 |

**Rows linearly dependent**

# Linear dependence between rows

**Non-singular matrix**

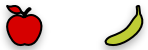

| | |
|---|---|
| 1 | 1 |
| 1 | 2 |

| | | | | | |
|---|---|---|---|---|---|
| 1 | 1 | x ? | = | 1 | 2 |

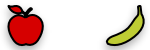

**Singular matrix**

| | |
|---|---|
| 1 | 1 |
| 2 | 2 |

| | | | | | |
|---|---|---|---|---|---|
| 1 | 1 | x 2 | = | 2 | 2 |

**Rows linearly dependent**

# Linear dependence between rows

**Non-singular matrix**

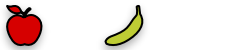

| | |
|---|---|
| 1 | 1 |
| 1 | 2 |

| | | | | | |
|---|---|---|---|---|---|
| 1 | 1 | x ? | = | 1 | 2 |

**Rows linearly independent**

**Singular matrix**

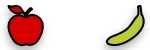

| | |
|---|---|
| 1 | 1 |
| 2 | 2 |

| | | | | | |
|---|---|---|---|---|---|
| 1 | 1 | x 2 | = | 2 | 2 |

**Rows linearly dependent**

# Determinant

| | |
|---|---|
| a | b |
| c | d |

**Matrix is singular if**

| | | | | | |
|---|---|---|---|---|---|
| a | b | * k | = | c | d |

# Determinant

$$ak = c$$

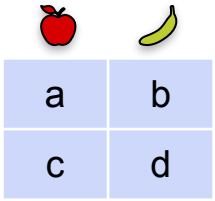


**Matrix is singular if**

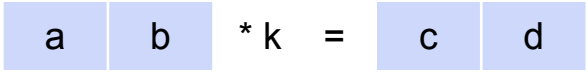

# Determinant

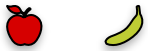

| | |
|---|---|
| a | b |
| c | d |

$$ak = c$$

$$bk = d$$

**Matrix is singular if**

| | | | | | |
|---|---|---|---|---|---|
| a | b | * k | = | c | d |

# Determinant

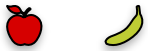

| | |
|---|---|
| a | b |
| c | d |

$$ak = c$$

$$bk = d$$

$$\frac{c}{a} = \frac{d}{b} = k$$

**Matrix is singular if**

| | | | | | |
|---|---|---|---|---|---|
| a | b | * k | = | c | d |

# Determinant

| | |
|---|---|
| a | b |
| c | d |

**Matrix is singular if**

| | | | | | |
|---|---|---|---|---|---|
| a | b | * k | = | c | d |

$$ak = c$$

$$bk = d$$

$$\frac{c}{a} = \frac{d}{b} = k$$

$$ad = bc$$

# Determinant

| | |
|---|---|
| a | b |
| c | d |

**Matrix is singular if**

| | | | | | |
|---|---|---|---|---|---|
| a | b | * k | = | c | d |

$$ak = c$$

$$bk = d$$

$$\frac{c}{a} = \frac{d}{b} = k$$

$$ad = bc$$

$$ad - bc = 0$$

# Determinant

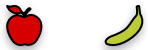

| | |
|---|---|
| a | b |
| c | d |

**Matrix is singular if**

| | | | | | |
|---|---|---|---|---|---|
| a | b | * k | = | c | d |

$$ak = c$$

$$bk = d$$

$$\frac{c}{a} = \frac{d}{b} = k$$

$$ad = bc$$

**Determinant**

$$\boxed{ad - bc} = 0$$

# Determinant

| | |
|---|---|
| a | b |
| c | d |

**Determinant** $= ad - bc$

$$ak = c$$

$$bk = d$$

$$\frac{c}{a} = \frac{d}{b} = k$$

$$ad = bc$$

**Matrix is singular if**

| | | | | | |
|---|---|---|---|---|---|
| a | b | * k | = | c | d |

**Determinant**

$$\boxed{ad - bc} = 0$$

# Determinant

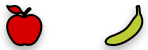

| | |
|---|---|
| a | b |
| c | d |

**Determinant** $= ad - bc$

| | |
|---|---|
| a | |
| | d |

$$ak = c$$

$$bk = d$$

$$\frac{c}{a} = \frac{d}{b} = k$$

$$ad = bc$$

**Matrix is singular if**

| | | | | | |
|---|---|---|---|---|---|
| a | b | * k | = | c | d |

**Determinant**

$$\boxed{ad - bc} = 0$$

# Determinant

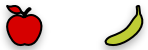

| | |
|---|---|
| a | b |
| c | d |

**Determinant** $= ad - bc$

| | | |
|---|---|---|
| a | | - |
| | d | |

$$ak = c$$

$$bk = d$$

$$\frac{c}{a} = \frac{d}{b} = k$$

$$ad = bc$$

**Matrix is singular if**

| | | | | | |
|---|---|---|---|---|---|
| a | b | * k | = | c | d |

**Determinant**

$$\boxed{ad - bc} = 0$$

# Determinant

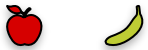

| | |
|---|---|
| a | b |
| c | d |

**Determinant** $= ad - bc$

a d - b c

$$ak = c$$

$$bk = d$$

$$\frac{c}{a} = \frac{d}{b} = k$$

**Matrix is singular if**

| | | | | | |
|---|---|---|---|---|---|
| a | b | * k = | c | d | |

$$ad = bc$$

**Determinant**

$$\boxed{ad - bc} = 0$$

# Determinant

**Non-singular matrix**

| | |
|---|---|
| 1 | 1 |
| 1 | 2 |

**Singular matrix**

| | |
|---|---|
| 1 | 1 |
| 2 | 2 |

# Determinant

**Non-singular matrix**

| | |
|---|---|
| 1 | 1 |
| 1 | 2 |

**Determinant**

$$\begin{matrix} 1 & \\ & 2 \end{matrix} - \begin{matrix} & 1 \\ 1 & \end{matrix}$$

**Singular matrix**

| | |
|---|---|
| 1 | 1 |
| 2 | 2 |

# Determinant

**Non-singular matrix**

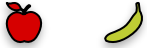

| | |
|---|---|
| 1 | 1 |
| 1 | 2 |

**Determinant**

$$\begin{matrix} 1 & & \\ & 2 & \end{matrix} \; - \; \begin{matrix} & & 1 \\ & 1 & \end{matrix}$$

$$1 \cdot 2 - 1 \cdot 1 = 1$$

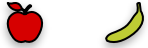

**Singular matrix**

| | |
|---|---|
| 1 | 1 |
| 2 | 2 |

# Determinant

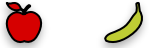

**Non-singular matrix**

| | |
|---|---|
| 1 | 1 |
| 1 | 2 |

**Determinant**

$$\begin{matrix} 1 & & \\ & 2 & \end{matrix} - \begin{matrix} & & 1 \\ & 1 & \end{matrix}$$

$$1 \cdot 2 - 1 \cdot 1 = 1$$

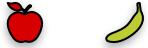

**Singular matrix**

| | |
|---|---|
| 1 | 1 |
| 2 | 2 |

**Determinant**

$$\begin{matrix} 1 & & \\ & 2 & \end{matrix} - \begin{matrix} & & 1 \\ & 2 & \end{matrix}$$

# Determinant

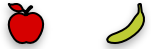

**Non-singular matrix**

| | |
|---|---|
| 1 | 1 |
| 1 | 2 |

**Determinant**

$$\begin{matrix} 1 & & \\ & 2 & \end{matrix} - \begin{matrix} & & 1 \\ & 1 & \end{matrix}$$

$$1 \cdot 2 - 1 \cdot 1 = 1$$

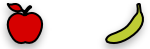

**Singular matrix**

| | |
|---|---|
| 1 | 1 |
| 2 | 2 |

**Determinant**

$$\begin{matrix} 1 & & \\ & 2 & \end{matrix} - \begin{matrix} & & 1 \\ & 2 & \end{matrix}$$

$$1 \cdot 2 - 2 \cdot 1 = 0$$

# Determinant

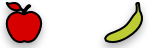

**Non-singular matrix**

| | |
|---|---|
| 1 | 1 |
| 1 | 2 |

**Determinant**

$$\begin{matrix} 1 & & \\ & 2 & \end{matrix} - \begin{matrix} & & 1 \\ & 1 & \end{matrix}$$

$$1 \cdot 2 - 1 \cdot 1 = 1$$

**Singular matrix**

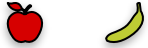

| | |
|---|---|
| 1 | 1 |
| 2 | 2 |

**Determinant**

$$\begin{matrix} 1 & & \\ & 2 & \end{matrix} - \begin{matrix} & & 1 \\ & 2 & \end{matrix}$$

$$1 \cdot 2 - 2 \cdot 1 = 0$$

# Determinant

**Non-singular matrix**

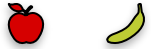

| | |
|---|---|
| 1 | 1 |
| 1 | 2 |

**Determinant**

$$\begin{matrix} 1 & & \\ & 2 & \end{matrix} \; - \; \begin{matrix} & & 1 \\ & 1 & \end{matrix}$$

$$1 \cdot 2 - 1 \cdot 1 = 1$$

**Singular matrix**

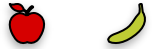

| | |
|---|---|
| 1 | 1 |
| 2 | 2 |

**Determinant**

$$\begin{matrix} 1 & & \\ & 2 & \end{matrix} \; - \; \begin{matrix} & & 1 \\ & 2 & \end{matrix}$$

$$1 \cdot 2 - 2 \cdot 1 = 0$$

# Determinant and singularity

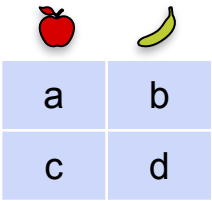


$$ad - bc$$

# Determinant and singularity

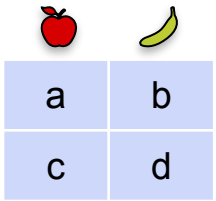


$$ad - bc$$

**Matrix is singular** ⟷ **Determinant is zero**

# Quiz: Determinant

**Problem 1:** Find the determinant of the following matrices

**Matrix 1**

| | |
|---|---|
| 5 | 1 |
| -1 | 3 |

**Matrix 2**

| | |
|---|---|
| 2 | -1 |
| -6 | 3 |

**Problem 2:** Are these matrices singular or non-singular?

# Solutions: Determinant

**Matrix 1:** det = $5 \cdot 3 - 1 \cdot (-1) = 15 + 1 = 16$

| | |
|---|---|
| 5 | 1 |
| -1 | 3 |

**Non-singular**

**Matrix 2:** det = $2 \cdot 3 - (-1) \cdot (-6) = 6 - 6 = 0$

| | |
|---|---|
| 2 | -1 |
| -6 | 3 |

**Singular**

DeepLearning.AI

# System of Linear Equations

## System of equations (3x3)

# Quiz: Systems of equations

**Problem 1:** You're trying to figure out the price of apples, bananas, and cherries at the store. You go three days in a row, and bring this information.

- **Day 1:** You bought an apple, a banana, and a cherry, and paid $10.
- **Day 2:** You bought an apple, two bananas, and a cherry, and paid $15.
- **Day 3:** You bought an apple, a banana, and two cherries, and paid $12.

How much does each fruit cost?

# Solution: Systems of equations

# Solution: Systems of equations

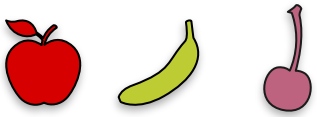

# Solution: Systems of equations

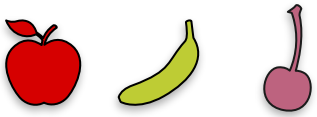

$10

# Solution: Systems of equations

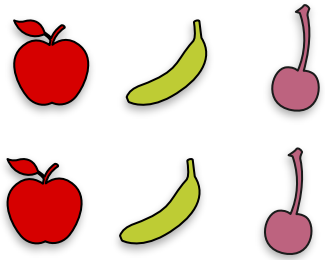

$10

# Solution: Systems of equations

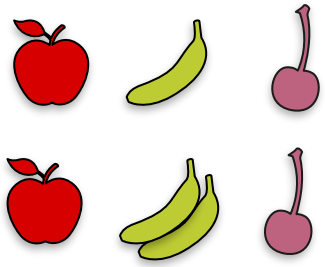

$10

# Solution: Systems of equations

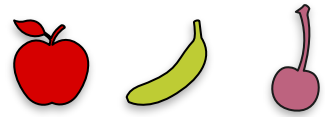

$10

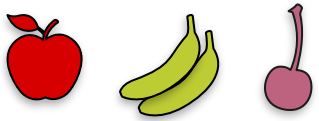

$15

# Solution: Systems of equations

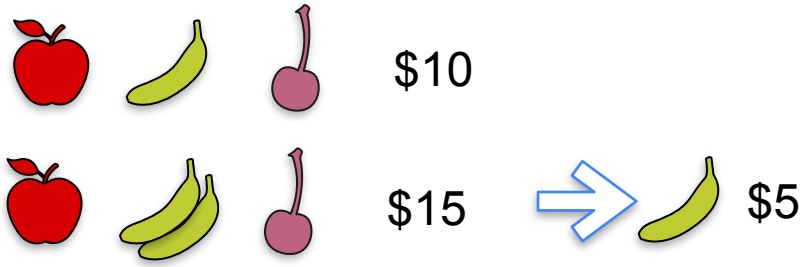

# Solution: Systems of equations

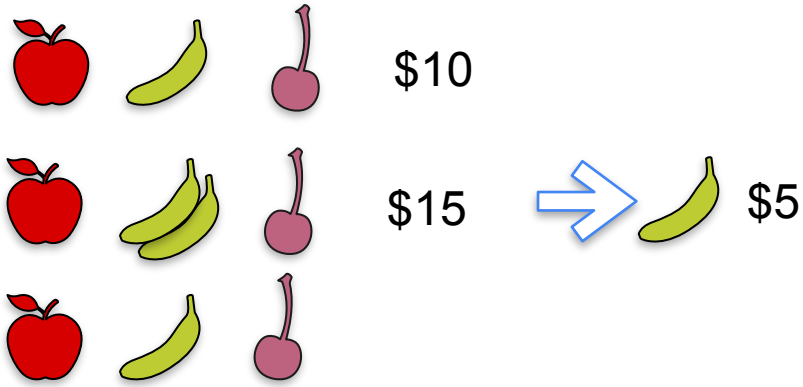

# Solution: Systems of equations

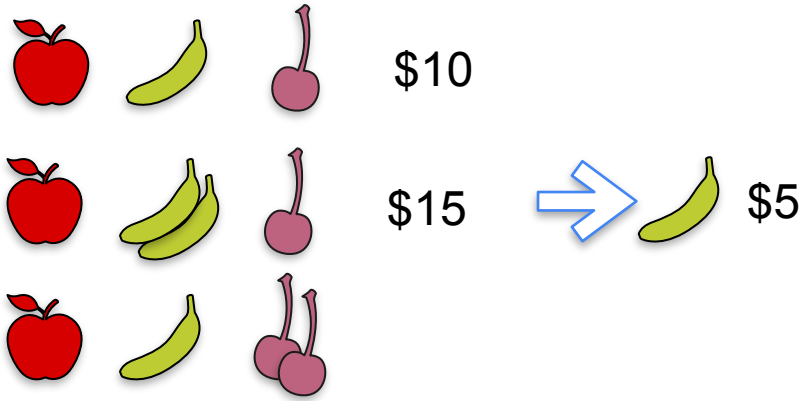

# Solution: Systems of equations

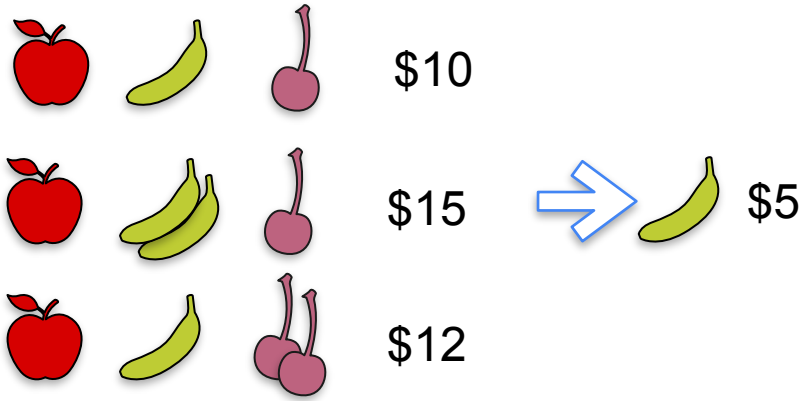

# Solution: Systems of equations

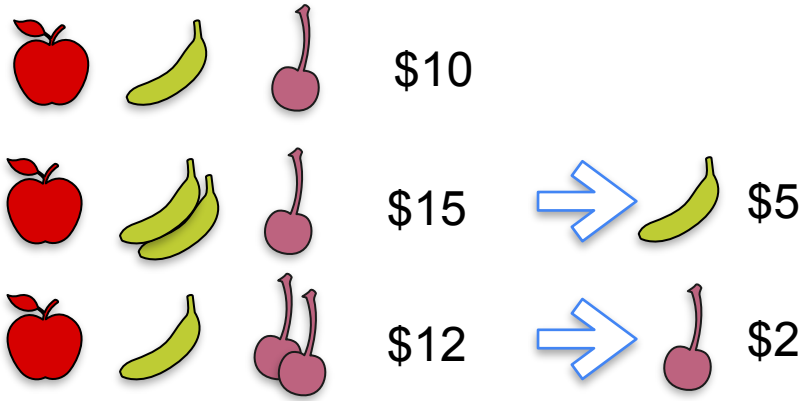

# Solution: Systems of equations

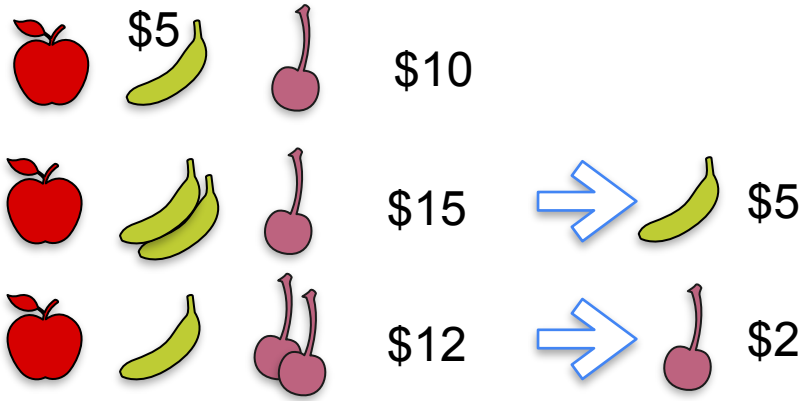

# Solution: Systems of equations

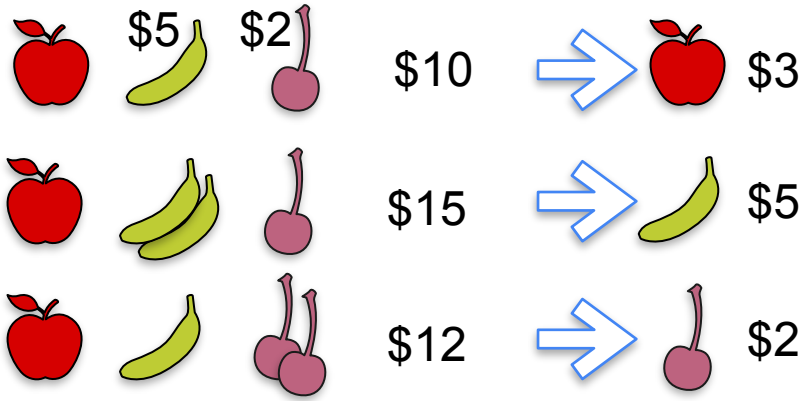

# Solution: Systems of equations

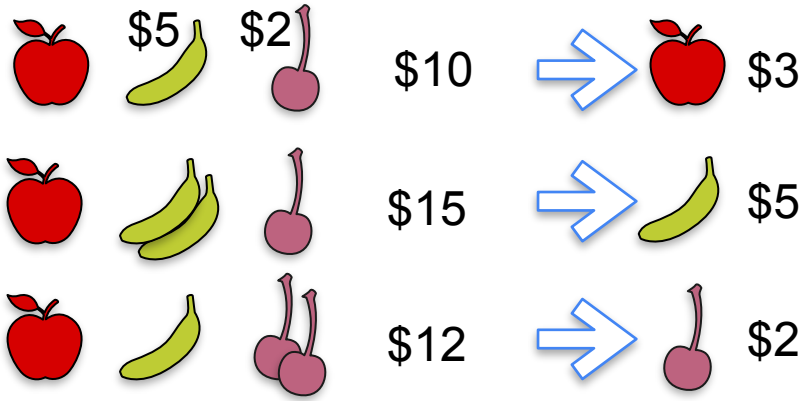


**System of equations 1**

$$a + b + c = 10$$
$$a + 2b + c = 15$$
$$a + b + 2c = 12$$

# Solution: Systems of equations

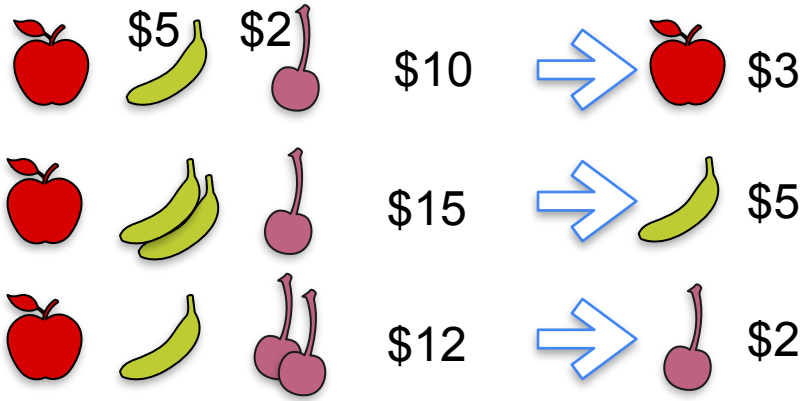


**System of equations 1**

$$a + b + c = 10$$
$$a + 2b + c = 15$$
$$a + b + 2c = 12$$

**Solution**

$a = 3$
$b = 5$
$c = 2$

# Quiz: More systems of equations

**System 2**

$$a + b + c = 10$$
$$a + b + 2c = 15$$
$$a + b + 3c = 20$$

**System 3**

$$a + b + c = 10$$
$$a + b + 2c = 15$$
$$a + b + 3c = 18$$

**System 4**

$$a + b + c = 10$$
$$2a + 2b + 2c = 20$$
$$3a + 3b + 3c = 30$$

# Solutions: More systems of equations

**System 2**

$$a + b + c = 10$$
$$a + b + 2c = 15$$
$$a + b + 3c = 20$$

**System 3**

$$a + b + c = 10$$
$$a + b + 2c = 15$$
$$a + b + 3c = 18$$

**System 4**

$$a + b + c = 10$$
$$2a + 2b + 2c = 20$$
$$3a + 3b + 3c = 30$$

# Solutions: More systems of equations

**System 2**

$$a + b + c = 10$$
$$a + b + 2c = 15$$
$$a + b + 3c = 20$$

**Infinitely many sols.**

**System 3**

$$a + b + c = 10$$
$$a + b + 2c = 15$$
$$a + b + 3c = 18$$

**System 4**

$$a + b + c = 10$$
$$2a + 2b + 2c = 20$$
$$3a + 3b + 3c = 30$$

# Solutions: More systems of equations

**System 2**

$a + b + c = 10$
$a + b + 2c = 15$
$a + b + 3c = 20$

**Infinitely many sols.**

$c = 5$

**System 3**

$a + b + c = 10$
$a + b + 2c = 15$
$a + b + 3c = 18$

**System 4**

$a + b + c = 10$
$2a + 2b + 2c = 20$
$3a + 3b + 3c = 30$

# Solutions: More systems of equations

**System 2**

$a + b + c = 10$
$a + b + 2c = 15$
$a + b + 3c = 20$

**Infinitely many sols.**

$c = 5$

$a + b = 5$

**System 3**

$a + b + c = 10$
$a + b + 2c = 15$
$a + b + 3c = 18$

**System 4**

$a + b + c = 10$
$2a + 2b + 2c = 20$
$3a + 3b + 3c = 30$

# Solutions: More systems of equations

**System 2**

$a + b + c = 10$
$a + b + 2c = 15$
$a + b + 3c = 20$

**Infinitely many sols.**

$c = 5$

$a + b = 5$

(0,5,5), (1,4,5), (2,3,5), …

**System 3**

$a + b + c = 10$
$a + b + 2c = 15$
$a + b + 3c = 18$

**System 4**

$a + b + c = 10$
$2a + 2b + 2c = 20$
$3a + 3b + 3c = 30$

# Solutions: More systems of equations

**System 2**

$a + b + c = 10$
$a + b + 2c = 15$
$a + b + 3c = 20$

**Infinitely many sols.**

$c = 5$

$a + b = 5$

(0,5,5), (1,4,5), (2,3,5), …

**System 3**

$a + b + c = 10$
$a + b + 2c = 15$
$a + b + 3c = 18$

**No solutions**

**System 4**

$a + b + c = 10$
$2a + 2b + 2c = 20$
$3a + 3b + 3c = 30$

# Solutions: More systems of equations

**System 2**

$a + b + c = 10$
$a + b + 2c = 15$
$a + b + 3c = 20$

**Infinitely many sols.**

$c = 5$

$a + b = 5$

(0,5,5), (1,4,5), (2,3,5), …

**System 3**

$a + b + c = 10$
$a + b + 2c = 15$
$a + b + 3c = 18$

**No solutions**

From 1st and 2nd:
$c = 5$
From 2nd and 3rd:
$c = 3$

**System 4**

$a + b + c = 10$
$2a + 2b + 2c = 20$
$3a + 3b + 3c = 30$

# Solutions: More systems of equations

**System 2**

$a + b + c = 10$
$a + b + 2c = 15$
$a + b + 3c = 20$

**Infinitely many sols.**

$c = 5$

$a + b = 5$

(0,5,5), (1,4,5), (2,3,5), …

**System 3**

$a + b + c = 10$
$a + b + 2c = 15$
$a + b + 3c = 18$

**No solutions**

From 1st and 2nd:
$c = 5$
From 2nd and 3rd:
$c = 3$

**System 4**

$a + b + c = 10$
$2a + 2b + 2c = 20$
$3a + 3b + 3c = 30$

**Infinitely many solutions**

# Solutions: More systems of equations

**System 2**

$a + b + c = 10$
$a + b + 2c = 15$
$a + b + 3c = 20$

**Infinitely many sols.**

$c = 5$

$a + b = 5$

(0,5,5), (1,4,5), (2,3,5), …

**System 3**

$a + b + c = 10$
$a + b + 2c = 15$
$a + b + 3c = 18$

**No solutions**

From 1st and 2nd:
$c = 5$
From 2nd and 3rd:
$c = 3$

**System 4**

$a + b + c = 10$
$2a + 2b + 2c = 20$
$3a + 3b + 3c = 30$

**Infinitely many solutions**

Any 3 numbers that add to 10 work.
(0,0,10), (2,7,1), …

DeepLearning.AI

# System of Linear Equations

## Singular vs non-singular matrices

# Constants don’t matter for singularity

**System 1**

$a + b + c = 10$
$a + 2b + c = 15$
$a + b + 2c = 12$

**System 2**

$a + b + c = 10$
$a + b + 2c = 15$
$a + b + 3c = 20$

**System 3**

$a + b + c = 10$
$a + b + 2c = 15$
$a + b + 3c = 18$

**System 4**

$a + b + c = 10$
$2a + 2b + 2c = 15$
$3a + 3b + 3c = 20$

# Constants don’t matter for singularity

**System 1**

$a + b + c = 10$
$a + 2b + c = 15$
$a + b + 2c = 12$

**System 2**

$a + b + c = 10$
$a + b + 2c = 15$
$a + b + 3c = 20$

**System 3**

$a + b + c = 10$
$a + b + 2c = 15$
$a + b + 3c = 18$

**System 4**

$a + b + c = 10$
$2a + 2b + 2c = 15$
$3a + 3b + 3c = 20$

**Unique solution**

# Constants don’t matter for singularity

**System 1**

$a + b + c = 10$
$a + 2b + c = 15$
$a + b + 2c = 12$

**Unique solution**

**System 2**

$a + b + c = 10$
$a + b + 2c = 15$
$a + b + 3c = 20$

**Infinite solutions**

**System 3**

$a + b + c = 10$
$a + b + 2c = 15$
$a + b + 3c = 18$

**System 4**

$a + b + c = 10$
$2a + 2b + 2c = 15$
$3a + 3b + 3c = 20$

# Constants don’t matter for singularity

**System 1**

$a + b + c = 10$
$a + 2b + c = 15$
$a + b + 2c = 12$

**Unique solution**

**System 2**

$a + b + c = 10$
$a + b + 2c = 15$
$a + b + 3c = 20$

**Infinite solutions**

**System 3**

$a + b + c = 10$
$a + b + 2c = 15$
$a + b + 3c = 18$

**No solutions**

**System 4**

$a + b + c = 10$
$2a + 2b + 2c = 15$
$3a + 3b + 3c = 20$

# Constants don’t matter for singularity

**System 1**

$a + b + c = 10$
$a + 2b + c = 15$
$a + b + 2c = 12$

**Unique solution**

**System 2**

$a + b + c = 10$
$a + b + 2c = 15$
$a + b + 3c = 20$

**Infinite solutions**

**System 3**

$a + b + c = 10$
$a + b + 2c = 15$
$a + b + 3c = 18$

**No solutions**

**System 4**

$a + b + c = 10$
$2a + 2b + 2c = 15$
$3a + 3b + 3c = 20$

**Infinite solutions**

# Constants don’t matter for singularity

| System 1 | System 2 | System 3 | System 4 |
|---|---|---|---|
| $a + b + c = 10$ | $a + b + c = 10$ | $a + b + c = 10$ | $a + b + c = 10$ |
| $a + 2b + c = 15$ | $a + b + 2c = 15$ | $a + b + 2c = 15$ | $2a + 2b + 2c = 15$ |
| $a + b + 2c = 12$ | $a + b + 3c = 20$ | $a + b + 3c = 18$ | $3a + 3b + 3c = 20$ |
| **Unique solution** | **Infinite solutions** | **No solutions** | **Infinite solutions** |

**Complete**

# Constants don’t matter for singularity

| System 1 | System 2 | System 3 | System 4 |
|---|---|---|---|
| $a + b + c = 10$ | $a + b + c = 10$ | $a + b + c = 10$ | $a + b + c = 10$ |
| $a + 2b + c = 15$ | $a + b + 2c = 15$ | $a + b + 2c = 15$ | $2a + 2b + 2c = 15$ |
| $a + b + 2c = 12$ | $a + b + 3c = 20$ | $a + b + 3c = 18$ | $3a + 3b + 3c = 20$ |
| **Unique solution** | **Infinite solutions** | **No solutions** | **Infinite solutions** |
| **Complete** | **Redundant** | | |

# Constants don’t matter for singularity

| System 1 | System 2 | System 3 | System 4 |
|---|---|---|---|
| $a + b + c = 10$ | $a + b + c = 10$ | $a + b + c = 10$ | $a + b + c = 10$ |
| $a + 2b + c = 15$ | $a + b + 2c = 15$ | $a + b + 2c = 15$ | $2a + 2b + 2c = 15$ |
| $a + b + 2c = 12$ | $a + b + 3c = 20$ | $a + b + 3c = 18$ | $3a + 3b + 3c = 20$ |
| **Unique solution** | **Infinite solutions** | **No solutions** | **Infinite solutions** |
| **Complete** | **Redundant** | **Contradictory** | |

# Constants don’t matter for singularity

| System 1 | System 2 | System 3 | System 4 |
|---|---|---|---|
| $a + b + c = 10$ | $a + b + c = 10$ | $a + b + c = 10$ | $a + b + c = 10$ |
| $a + 2b + c = 15$ | $a + b + 2c = 15$ | $a + b + 2c = 15$ | $2a + 2b + 2c = 15$ |
| $a + b + 2c = 12$ | $a + b + 3c = 20$ | $a + b + 3c = 18$ | $3a + 3b + 3c = 20$ |
| **Unique solution** | **Infinite solutions** | **No solutions** | **Infinite solutions** |
| **Complete** | **Redundant** | **Contradictory** | **Redundant** |

# Constants don’t matter for singularity

| System 1 | System 2 | System 3 | System 4 |
|---|---|---|---|
| $a + b + c = 10$ | $a + b + c = 10$ | $a + b + c = 10$ | $a + b + c = 10$ |
| $a + 2b + c = 15$ | $a + b + 2c = 15$ | $a + b + 2c = 15$ | $2a + 2b + 2c = 15$ |
| $a + b + 2c = 12$ | $a + b + 3c = 20$ | $a + b + 3c = 18$ | $3a + 3b + 3c = 20$ |
| **Unique solution** | **Infinite solutions** | **No solutions** | **Infinite solutions** |
| **Complete** | **Redundant** | **Contradictory** | **Redundant** |
| **Non-singular** | | | |

# Constants don’t matter for singularity

| System 1 | System 2 | System 3 | System 4 |
|---|---|---|---|
| $a + b + c = 10$ | $a + b + c = 10$ | $a + b + c = 10$ | $a + b + c = 10$ |
| $a + 2b + c = 15$ | $a + b + 2c = 15$ | $a + b + 2c = 15$ | $2a + 2b + 2c = 15$ |
| $a + b + 2c = 12$ | $a + b + 3c = 20$ | $a + b + 3c = 18$ | $3a + 3b + 3c = 20$ |
| **Unique solution** | **Infinite solutions** | **No solutions** | **Infinite solutions** |
| **Complete** | **Redundant** | **Contradictory** | **Redundant** |
| **Non-singular** | **Singular** | | |

# Constants don’t matter for singularity

| System 1 | System 2 | System 3 | System 4 |
|---|---|---|---|
| $a + b + c = 10$ | $a + b + c = 10$ | $a + b + c = 10$ | $a + b + c = 10$ |
| $a + 2b + c = 15$ | $a + b + 2c = 15$ | $a + b + 2c = 15$ | $2a + 2b + 2c = 15$ |
| $a + b + 2c = 12$ | $a + b + 3c = 20$ | $a + b + 3c = 18$ | $3a + 3b + 3c = 20$ |
| **Unique solution** | **Infinite solutions** | **No solutions** | **Infinite solutions** |
| **Complete** | **Redundant** | **Contradictory** | **Redundant** |
| **Non-singular** | **Singular** | **Singular** | |

# Constants don’t matter for singularity

| System 1 | System 2 | System 3 | System 4 |
|---|---|---|---|
| $a + b + c = 10$ | $a + b + c = 10$ | $a + b + c = 10$ | $a + b + c = 10$ |
| $a + 2b + c = 15$ | $a + b + 2c = 15$ | $a + b + 2c = 15$ | $2a + 2b + 2c = 15$ |
| $a + b + 2c = 12$ | $a + b + 3c = 20$ | $a + b + 3c = 18$ | $3a + 3b + 3c = 20$ |
| **Unique solution** | **Infinite solutions** | **No solutions** | **Infinite solutions** |
| **Complete** | **Redundant** | **Contradictory** | **Redundant** |
| **Non-singular** | **Singular** | **Singular** | **Singular** |

# Constants don’t matter for singularity

**System 1**

$$a + b + c = 10$$
$$a + 2b + c = 15$$
$$a + b + 2c = 12$$

$$\downarrow$$

$$a + b + c = 0$$
$$a + 2b + c = 0$$
$$a + b + 2c = 0$$

**System 2**

$$a + b + c = 10$$
$$a + b + 2c = 15$$
$$a + b + 3c = 20$$

$$\downarrow$$

$$a + b + c = 0$$
$$a + b + 2c = 0$$
$$a + b + 3c = 0$$

**System 3**

$$a + b + c = 10$$
$$a + b + 2c = 15$$
$$a + b + 3c = 18$$

$$\downarrow$$

$$a + b + c = 0$$
$$a + b + 2c = 0$$
$$a + b + 3c = 0$$

**System 4**

$$a + b + c = 10$$
$$2a + 2b + 2c = 20$$
$$3a + 3b + 3c = 30$$

$$\downarrow$$

$$a + b + c = 0$$
$$2a + 2b + 2c = 0$$
$$3a + 3b + 3c = 0$$

# Constants don’t matter for singularity

**System 1**

$a + b + c = 0$
$a + 2b + c = 0$
$a + b + 2c = 0$

**System 2**

$a + b + c = 0$
$a + b + 2c = 0$
$a + b + 3c = 0$

**System 3**

$a + b + c = 0$
$a + b + 2c = 0$
$a + b + 3c = 0$

**System 4**

$a + b + c = 0$
$2a + 2b + 2c = 0$
$3a + 3b + 3c = 0$

# Constants don’t matter for singularity

**System 1**

$a + b + c = 0$
$a + 2b + c = 0$
$a + b + 2c = 0$

**Unique solution:**
$a = 0$
$b = 0$
$c = 0$

**System 2**

$a + b + c = 0$
$a + b + 2c = 0$
$a + b + 3c = 0$

**System 3**

$a + b + c = 0$
$a + b + 2c = 0$
$a + b + 3c = 0$

**System 4**

$a + b + c = 0$
$2a + 2b + 2c = 0$
$3a + 3b + 3c = 0$

# Constants don’t matter for singularity

**System 1**

$a + b + c = 0$
$a + 2b + c = 0$
$a + b + 2c = 0$

**Unique solution:**
$a = 0$
$b = 0$
$c = 0$

**Complete**

**Non-singular**

**System 2**

$a + b + c = 0$
$a + b + 2c = 0$
$a + b + 3c = 0$

**System 3**

$a + b + c = 0$
$a + b + 2c = 0$
$a + b + 3c = 0$

**System 4**

$a + b + c = 0$
$2a + 2b + 2c = 0$
$3a + 3b + 3c = 0$

# Constants don’t matter for singularity

**System 1**

$a + b + c = 0$
$a + 2b + c = 0$
$a + b + 2c = 0$

**System 2**

$a + b + c = 0$
$a + b + 2c = 0$
$a + b + 3c = 0$

**System 3**

$a + b + c = 0$
$a + b + 2c = 0$
$a + b + 3c = 0$

**System 4**

$a + b + c = 0$
$2a + 2b + 2c = 0$
$3a + 3b + 3c = 0$

**Unique solution:**
$a = 0$
$b = 0$
$c = 0$

**Complete**

**Non-singular**

**Infinite solutions:**
$c = 0$
$a + b = 0$
(i.e., $a = -b$)

# Constants don’t matter for singularity

**System 1**

$a + b + c = 0$
$a + 2b + c = 0$
$a + b + 2c = 0$

**System 2**

$a + b + c = 0$
$a + b + 2c = 0$
$a + b + 3c = 0$

**System 3**

$a + b + c = 0$
$a + b + 2c = 0$
$a + b + 3c = 0$

**System 4**

$a + b + c = 0$
$2a + 2b + 2c = 0$
$3a + 3b + 3c = 0$

**Unique solution:**
$a = 0$
$b = 0$
$c = 0$

**Complete**

**Non-singular**

**Infinite solutions:**
$c = 0$
$a + b = 0$
(i.e., $a = -b$)

**Redundant**

**Singular**

# Constants don’t matter for singularity

**System 1**

$$a + b + c = 0$$
$$a + 2b + c = 0$$
$$a + b + 2c = 0$$

**Unique solution:**
$a = 0$
$b = 0$
$c = 0$

**Complete**

**Non-singular**

**System 2**

$$a + b + c = 0$$
$$a + b + 2c = 0$$
$$a + b + 3c = 0$$

**Infinite solutions:**
$c = 0$
$a + b = 0$
(i.e., $a = -b$)

**Redundant**

**Singular**

**System 3**

$$a + b + c = 0$$
$$a + b + 2c = 0$$
$$a + b + 3c = 0$$

**System 4**

$$a + b + c = 0$$
$$2a + 2b + 2c = 0$$
$$3a + 3b + 3c = 0$$

**Infinite solutions:**
$a + b + c = 0$
(i.e., $c = - a - b$)

# Constants don’t matter for singularity

**System 1**

$a + b + c = 0$
$a + 2b + c = 0$
$a + b + 2c = 0$

**Unique solution:**
$a = 0$
$b = 0$
$c = 0$

**Complete**

**Non-singular**

**System 2**

$a + b + c = 0$
$a + b + 2c = 0$
$a + b + 3c = 0$

**Infinite solutions:**
$c = 0$
$a + b = 0$
(i.e., $a = -b$)

**Redundant**

**Singular**

**System 3**

$a + b + c = 0$
$a + b + 2c = 0$
$a + b + 3c = 0$

**System 4**

$a + b + c = 0$
$2a + 2b + 2c = 0$
$3a + 3b + 3c = 0$

**Infinite solutions:**
$a + b + c = 0$
(i.e., $c = - a - b$)

**Redundant**

**Singular**

# Constants don’t matter for singularity

**System 1**

$a + b + c = 0$
$a + 2b + c = 0$
$a + b + 2c = 0$

**System 2**

$a + b + c = 0$
$a + b + 2c = 0$
$a + b + 3c = 0$

**System 3**

$a + b + c = 0$
$a + b + 2c = 0$
$a + b + 3c = 0$

**System 4**

$a + b + c = 0$
$2a + 2b + 2c = 0$
$3a + 3b + 3c = 0$

# Constants don’t matter for singularity

**System 1**

$a + b + c = 0$
$a + 2b + c = 0$
$a + b + 2c = 0$

| | | |
|---|---|---|
| 1 | 1 | 1 |
| 1 | 2 | 1 |
| 1 | 1 | 2 |

**System 2**

$a + b + c = 0$
$a + b + 2c = 0$
$a + b + 3c = 0$

**System 3**

$a + b + c = 0$
$a + b + 2c = 0$
$a + b + 3c = 0$

**System 4**

$a + b + c = 0$
$2a + 2b + 2c = 0$
$3a + 3b + 3c = 0$

# Constants don’t matter for singularity

**System 1**

$a + b + c = 0$
$a + 2b + c = 0$
$a + b + 2c = 0$

| | | |
|---|---|---|
| 1 | 1 | 1 |
| 1 | 2 | 1 |
| 1 | 1 | 2 |

**System 2**

$a + b + c = 0$
$a + b + 2c = 0$
$a + b + 3c = 0$

| | | |
|---|---|---|
| 1 | 1 | 1 |
| 1 | 1 | 2 |
| 1 | 1 | 3 |

**System 3**

$a + b + c = 0$
$a + b + 2c = 0$
$a + b + 3c = 0$

**System 4**

$a + b + c = 0$
$2a + 2b + 2c = 0$
$3a + 3b + 3c = 0$

# Constants don’t matter for singularity

**System 1**

$a + b + c = 0$
$a + 2b + c = 0$
$a + b + 2c = 0$

| | | |
|---|---|---|
| 1 | 1 | 1 |
| 1 | 2 | 1 |
| 1 | 1 | 2 |

**System 2**

$a + b + c = 0$
$a + b + 2c = 0$
$a + b + 3c = 0$

| | | |
|---|---|---|
| 1 | 1 | 1 |
| 1 | 1 | 2 |
| 1 | 1 | 3 |

**System 3**

$a + b + c = 0$
$a + b + 2c = 0$
$a + b + 3c = 0$

**System 4**

$a + b + c = 0$
$2a + 2b + 2c = 0$
$3a + 3b + 3c = 0$

| | | |
|---|---|---|
| 1 | 1 | 1 |
| 2 | 2 | 2 |
| 3 | 3 | 3 |

# Constants don’t matter for singularity

**System 1**

$a + b + c = 0$
$a + 2b + c = 0$
$a + b + 2c = 0$

| | | |
|---|---|---|
| 1 | 1 | 1 |
| 1 | 2 | 1 |
| 1 | 1 | 2 |

**Non-singular**

**System 2**

$a + b + c = 0$
$a + b + 2c = 0$
$a + b + 3c = 0$

| | | |
|---|---|---|
| 1 | 1 | 1 |
| 1 | 1 | 2 |
| 1 | 1 | 3 |

**System 3**

$a + b + c = 0$
$a + b + 2c = 0$
$a + b + 3c = 0$

**System 4**

$a + b + c = 0$
$2a + 2b + 2c = 0$
$3a + 3b + 3c = 0$

| | | |
|---|---|---|
| 1 | 1 | 1 |
| 2 | 2 | 2 |
| 3 | 3 | 3 |

# Constants don’t matter for singularity

**System 1**

$a + b + c = 0$
$a + 2b + c = 0$
$a + b + 2c = 0$

| | | |
|---|---|---|
| 1 | 1 | 1 |
| 1 | 2 | 1 |
| 1 | 1 | 2 |

**Non-singular**

**System 2**

$a + b + c = 0$
$a + b + 2c = 0$
$a + b + 3c = 0$

**System 3**

$a + b + c = 0$
$a + b + 2c = 0$
$a + b + 3c = 0$

| | | |
|---|---|---|
| 1 | 1 | 1 |
| 1 | 1 | 2 |
| 1 | 1 | 3 |

**Singular**

**System 4**

$a + b + c = 0$
$2a + 2b + 2c = 0$
$3a + 3b + 3c = 0$

| | | |
|---|---|---|
| 1 | 1 | 1 |
| 2 | 2 | 2 |
| 3 | 3 | 3 |

# Constants don’t matter for singularity

**System 1**

$a + b + c = 0$
$a + 2b + c = 0$
$a + b + 2c = 0$

| | | |
|---|---|---|
| 1 | 1 | 1 |
| 1 | 2 | 1 |
| 1 | 1 | 2 |

**Non-singular**

**System 2**

$a + b + c = 0$
$a + b + 2c = 0$
$a + b + 3c = 0$

**System 3**

$a + b + c = 0$
$a + b + 2c = 0$
$a + b + 3c = 0$

| | | |
|---|---|---|
| 1 | 1 | 1 |
| 1 | 1 | 2 |
| 1 | 1 | 3 |

**Singular**

**System 4**

$a + b + c = 0$
$2a + 2b + 2c = 0$
$3a + 3b + 3c = 0$

| | | |
|---|---|---|
| 1 | 1 | 1 |
| 2 | 2 | 2 |
| 3 | 3 | 3 |

**Singular**

DeepLearning.AI

# System of Linear Equations

## System of equations as planes (3x3)

# Linear equation in 2 variables -> Line

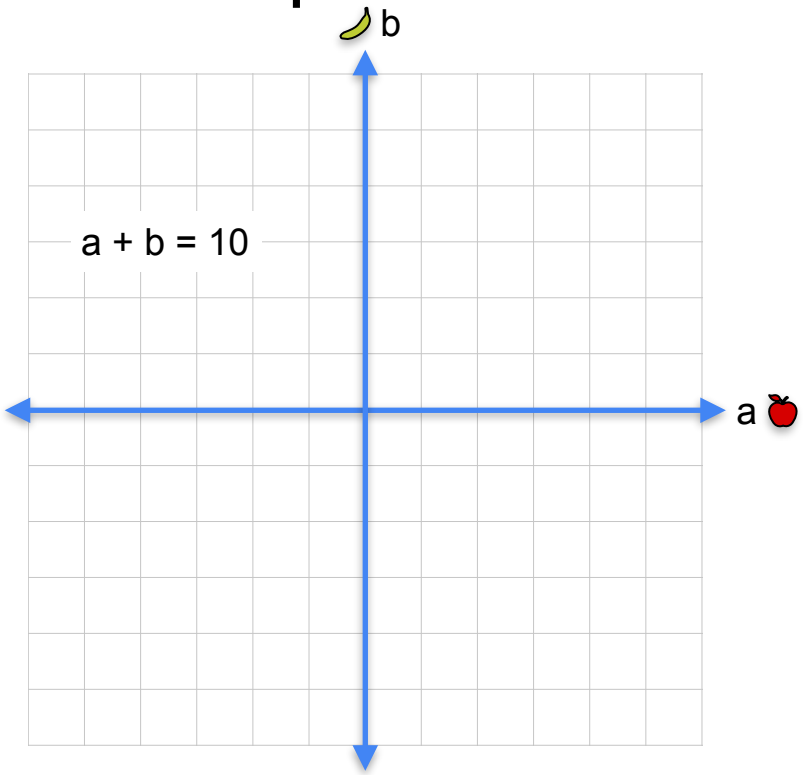


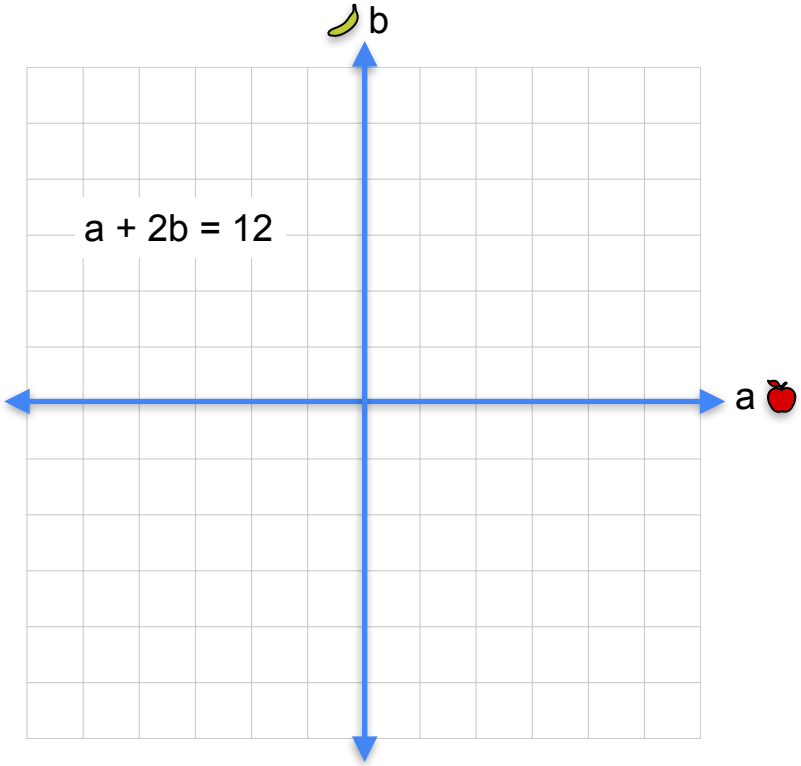

# Linear equation in 2 variables -> Line

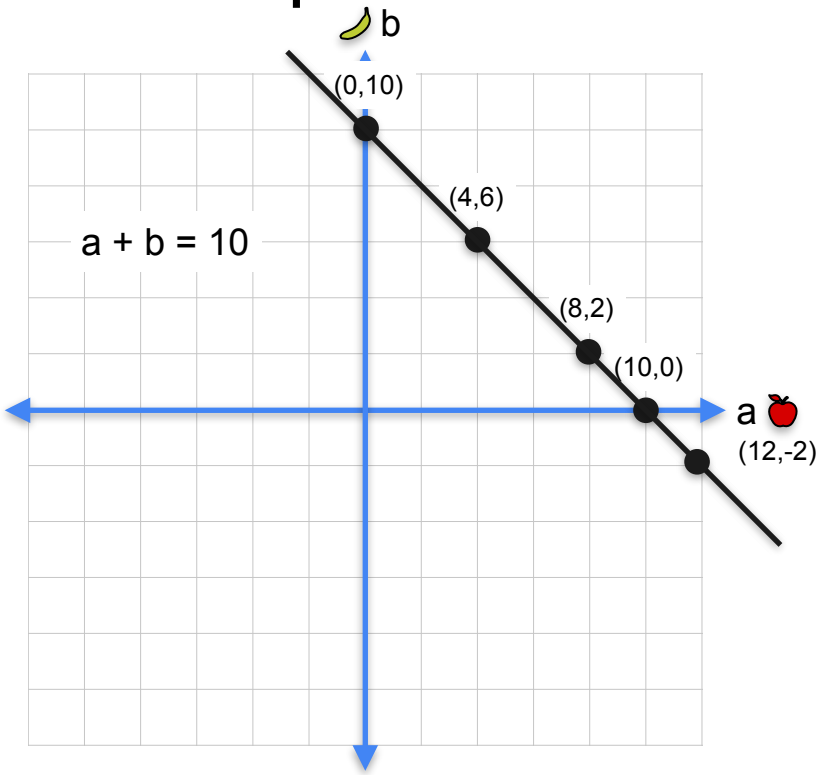


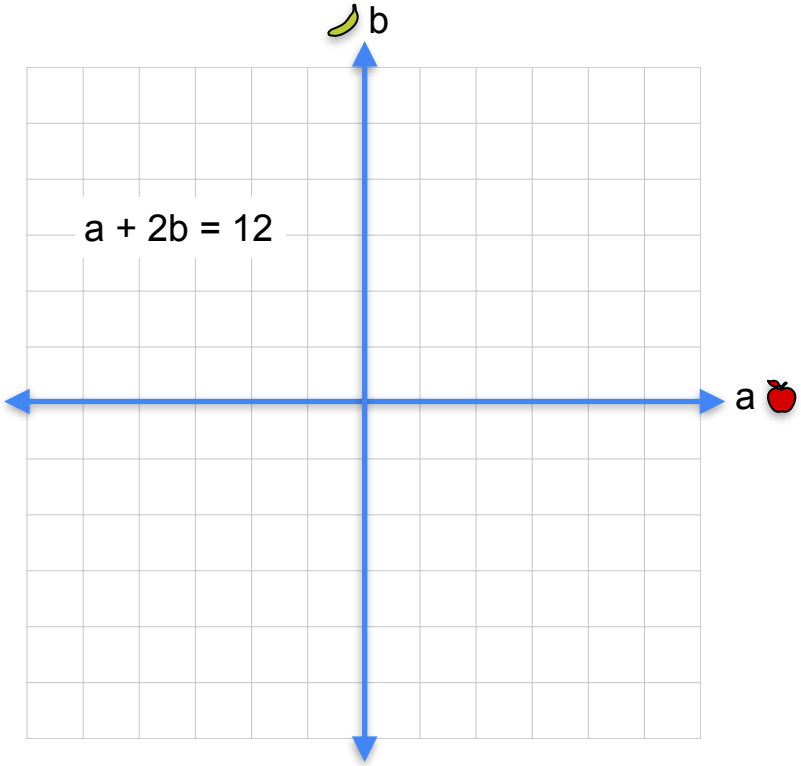

# Linear equation in 2 variables -> Line

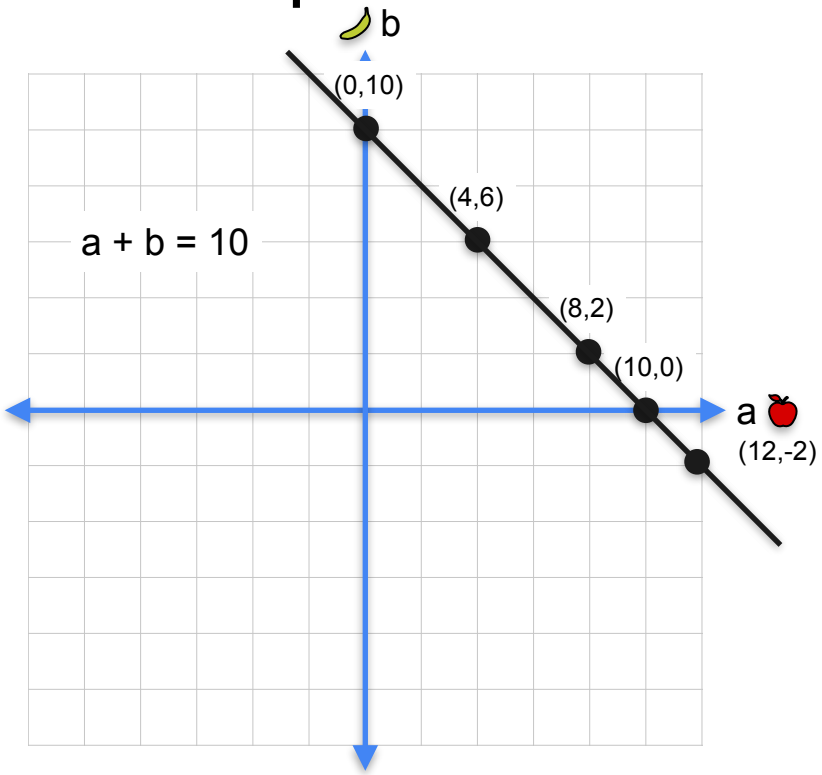


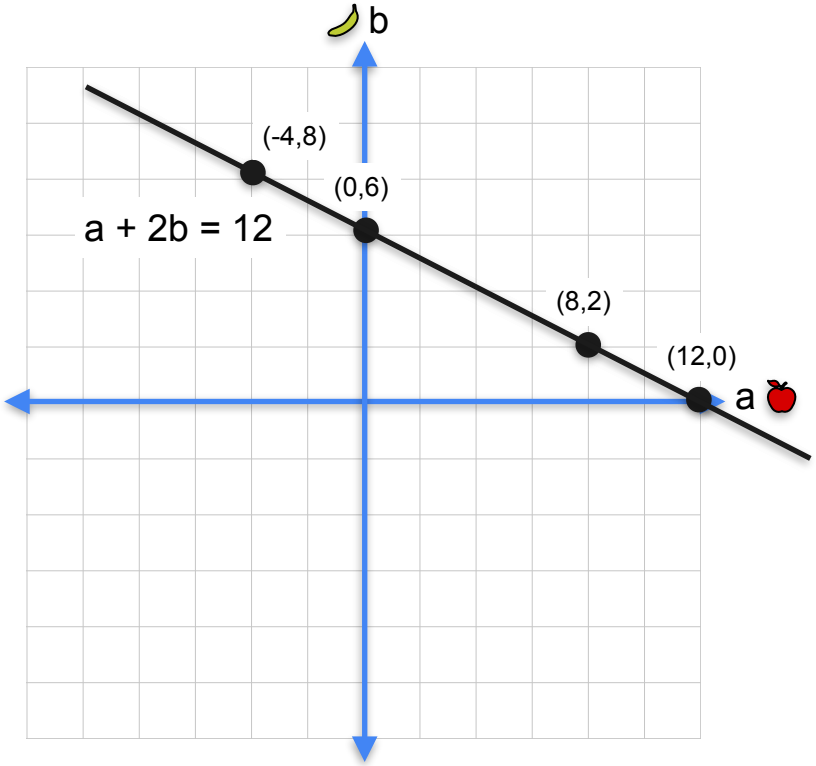

# Linear equation in 3 variables -> Plane

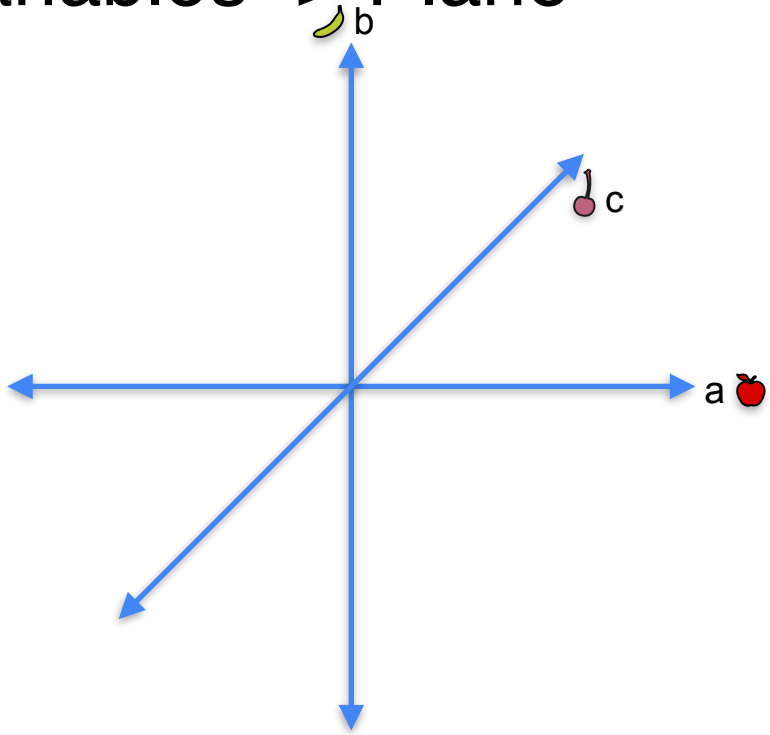

$a + b + c = 1$

# Linear equation in 3 variables -> Plane

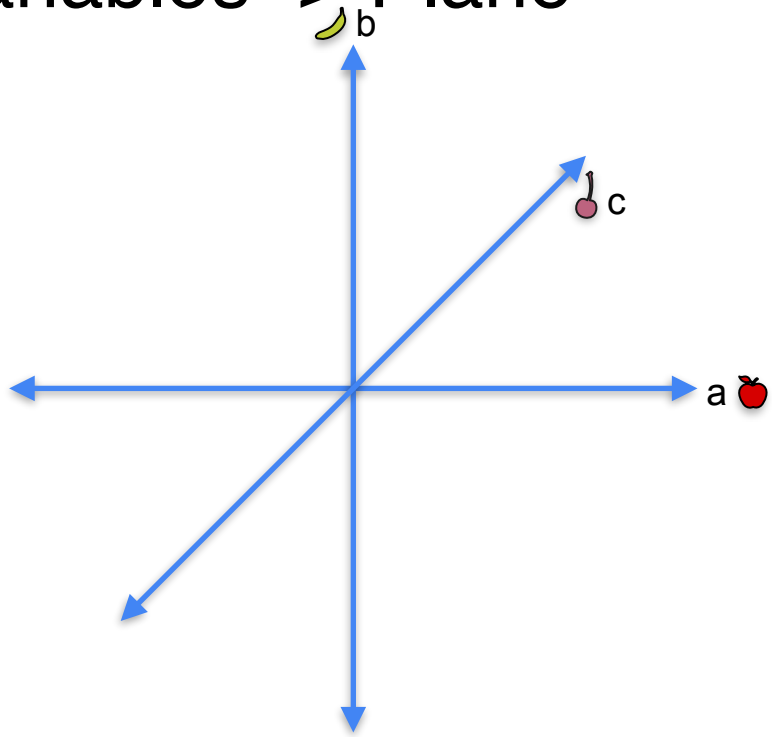

$a + b + c = 1$

$1 + 0 + 0 = 1$

# Linear equation in 3 variables -> Plane

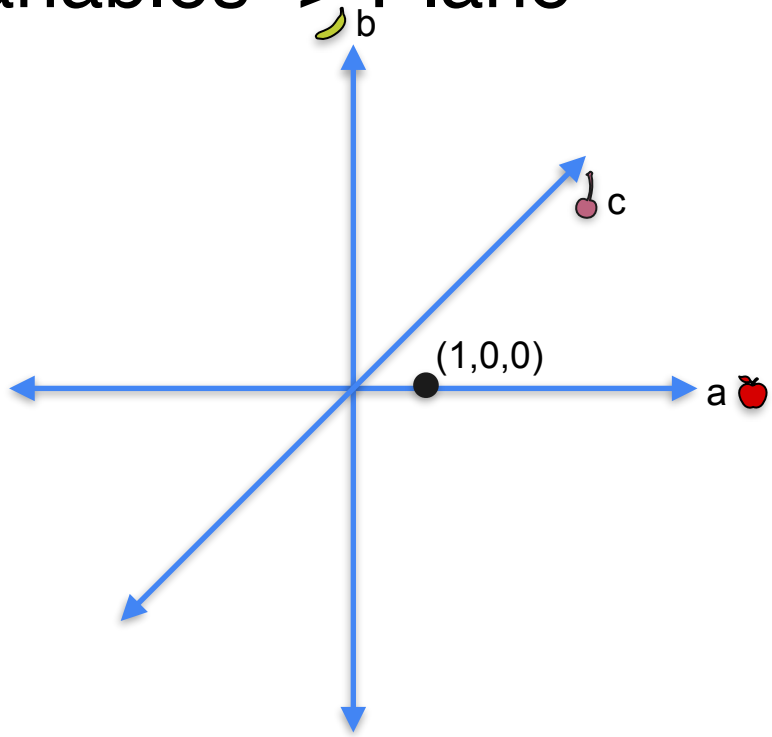

$a + b + c = 1$

$1 + 0 + 0 = 1$

# Linear equation in 3 variables -> Plane

$a + b + c = 1$

$1 + 0 + 0 = 1$

$0 + 1 + 0 = 1$

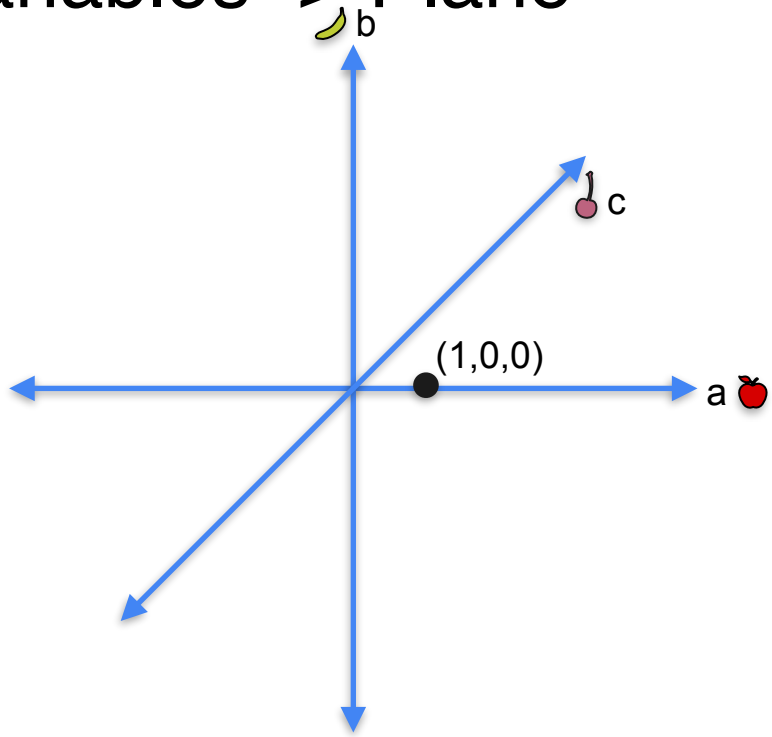

# Linear equation in 3 variables -> Plane

$a + b + c = 1$

$1 + 0 + 0 = 1$

$0 + 1 + 0 = 1$

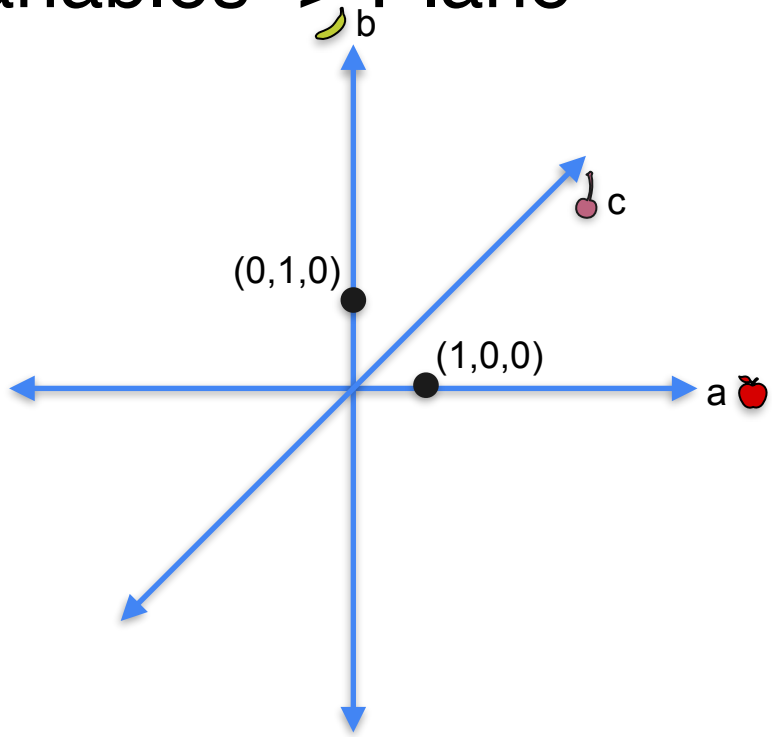

# Linear equation in 3 variables -> Plane

$a + b + c = 1$

$1 + 0 + 0 = 1$

$0 + 1 + 0 = 1$

$0 + 0 + 1 = 1$

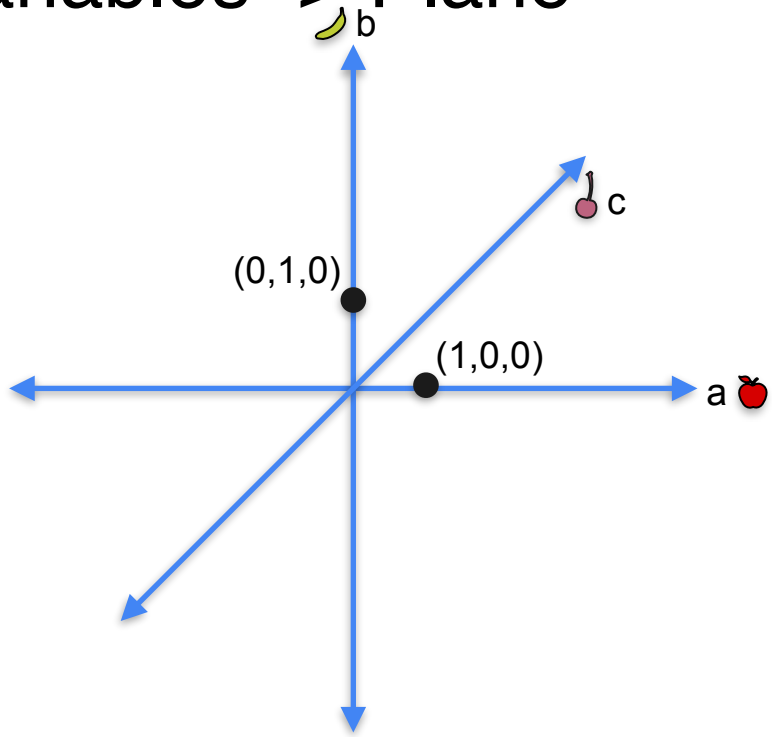

# Linear equation in 3 variables -> Plane

$a + b + c = 1$

$1 + 0 + 0 = 1$

$0 + 1 + 0 = 1$

$0 + 0 + 1 = 1$

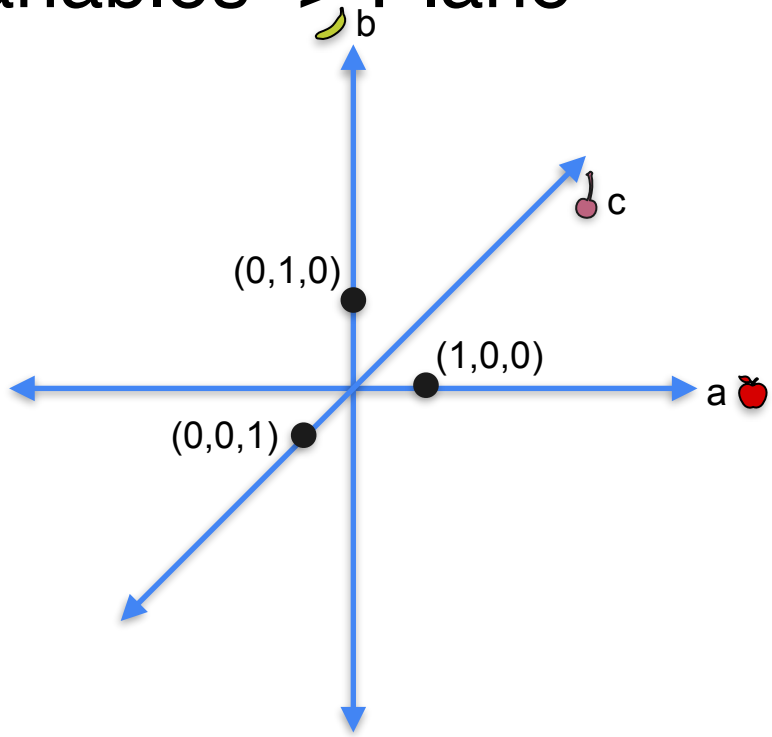

# Linear equation in 3 variables -> Plane

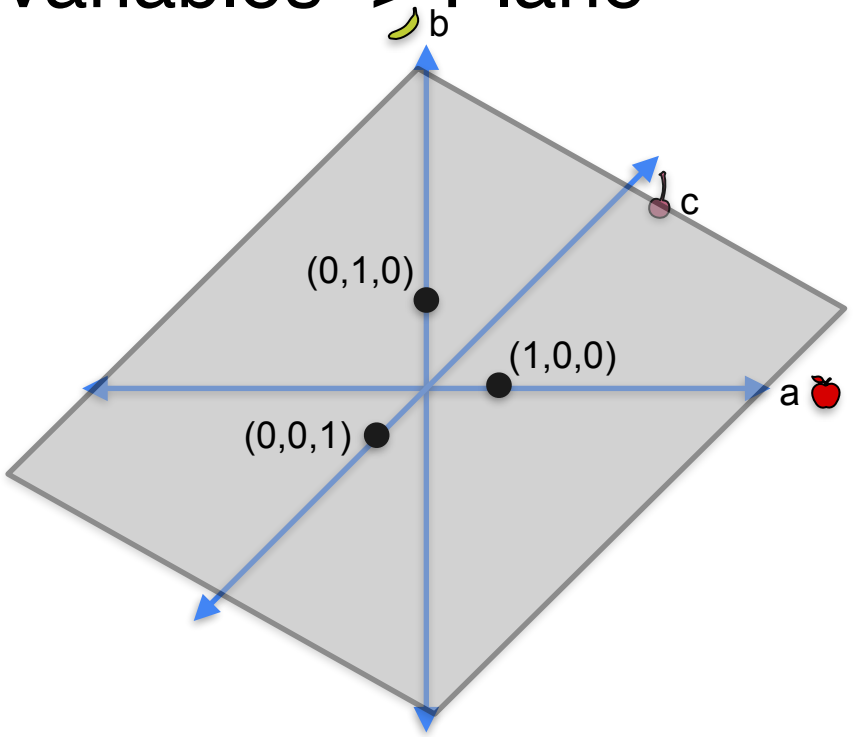

$a + b + c = 1$

$1 + 0 + 0 = 1$

$0 + 1 + 0 = 1$

$0 + 0 + 1 = 1$

# Linear equation in 3 variables -> Plane

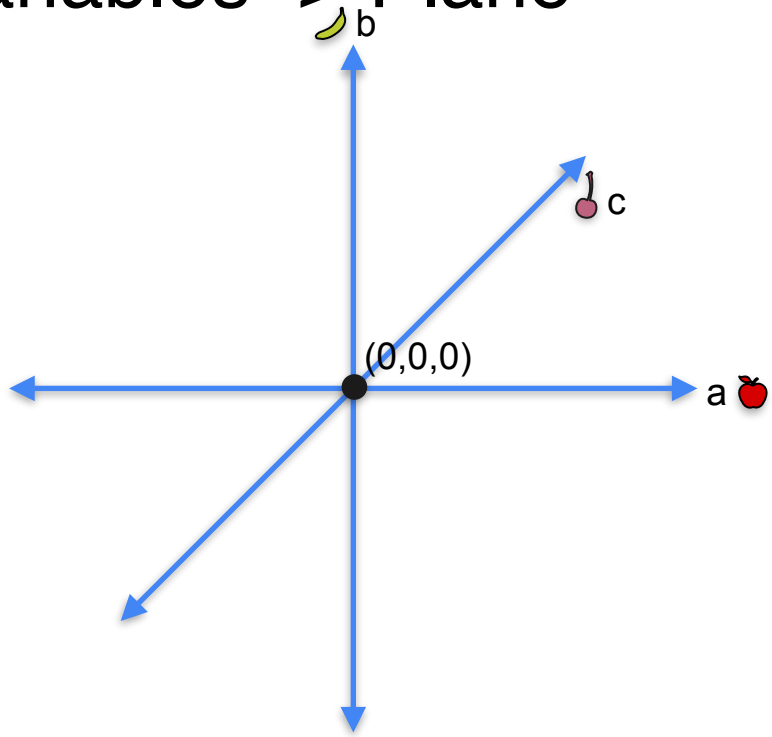

$3a - 5b + 2c = \mathbf{0}$

# Linear equation in 3 variables -> Plane

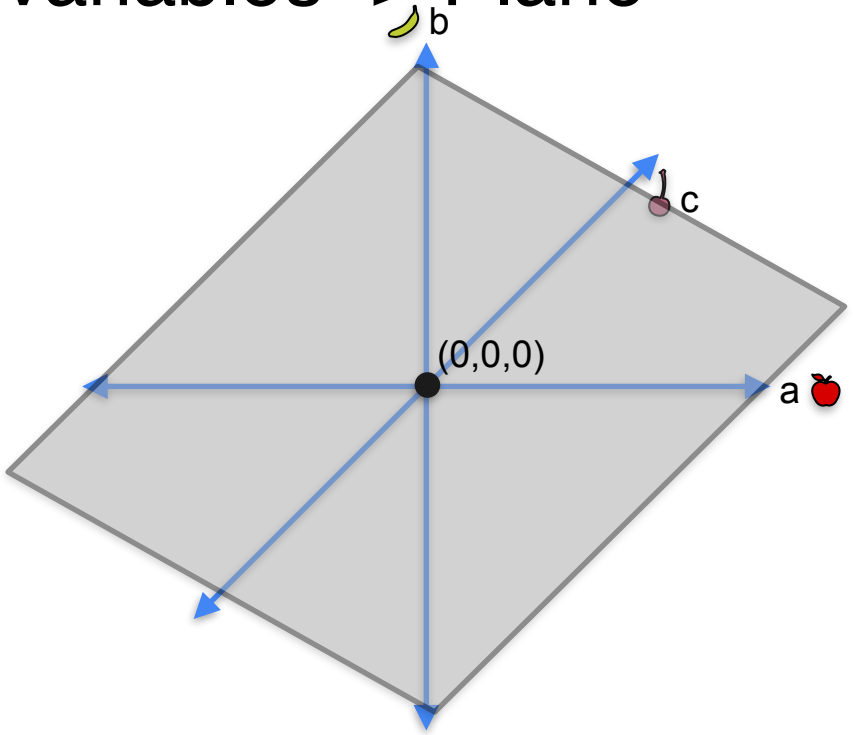

$3a - 5b + 2c = \mathbf{0}$

# Linear equation in 3 variables -> Plane

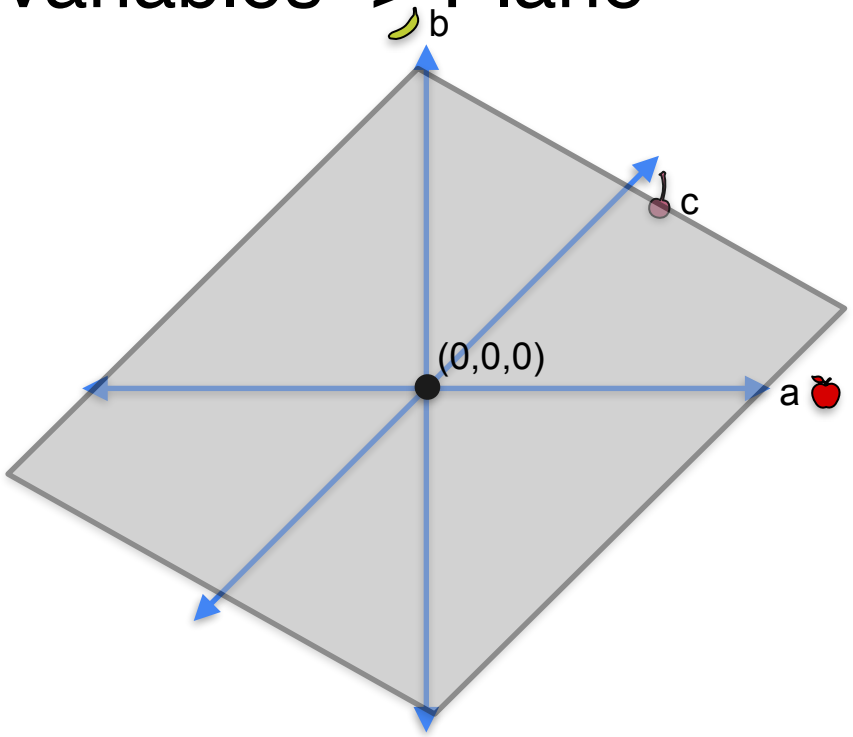

$3a - 5b + 2c = \mathbf{0}$

$3(0) + 5(0) + 2(0) = \mathbf{0}$

# System 1

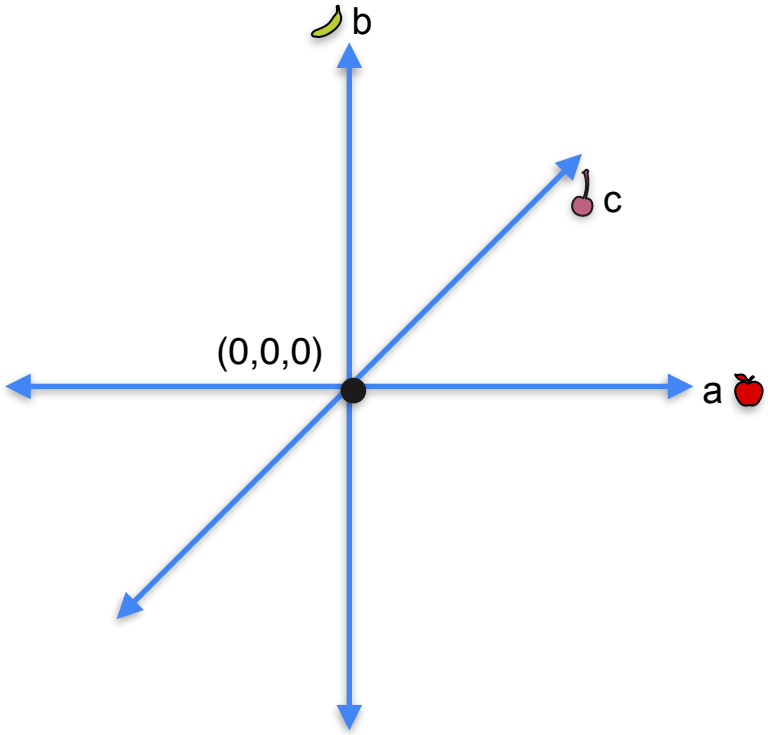

**System 1**

- $a + b + c = 0$
- $a + 2b + c = 0$
- $a + b + 2c = 0$

# System 1

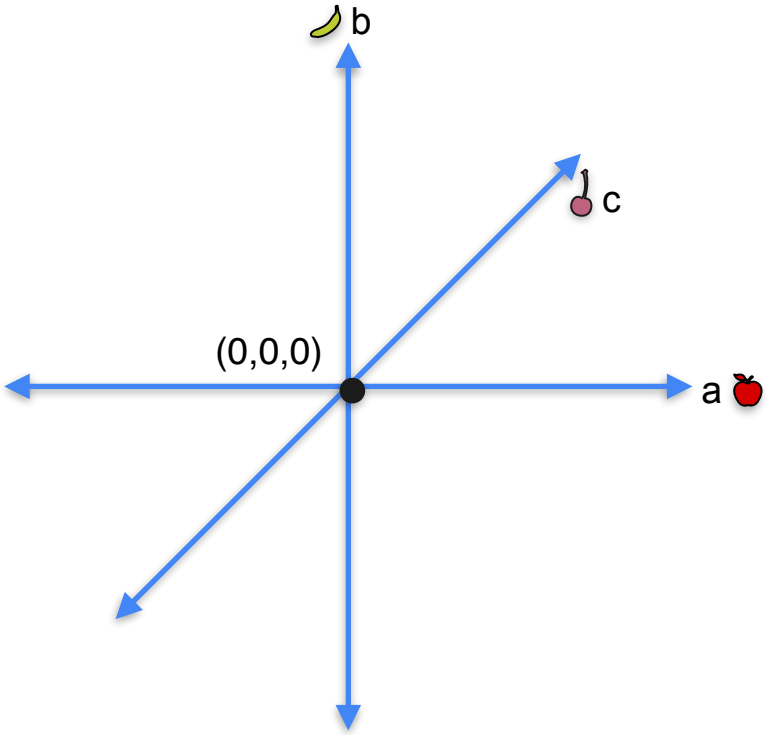

**System 1**

- $a + b + c = 0$
- $a + 2b + c = 0$
- $a + b + 2c = 0$

# System 1

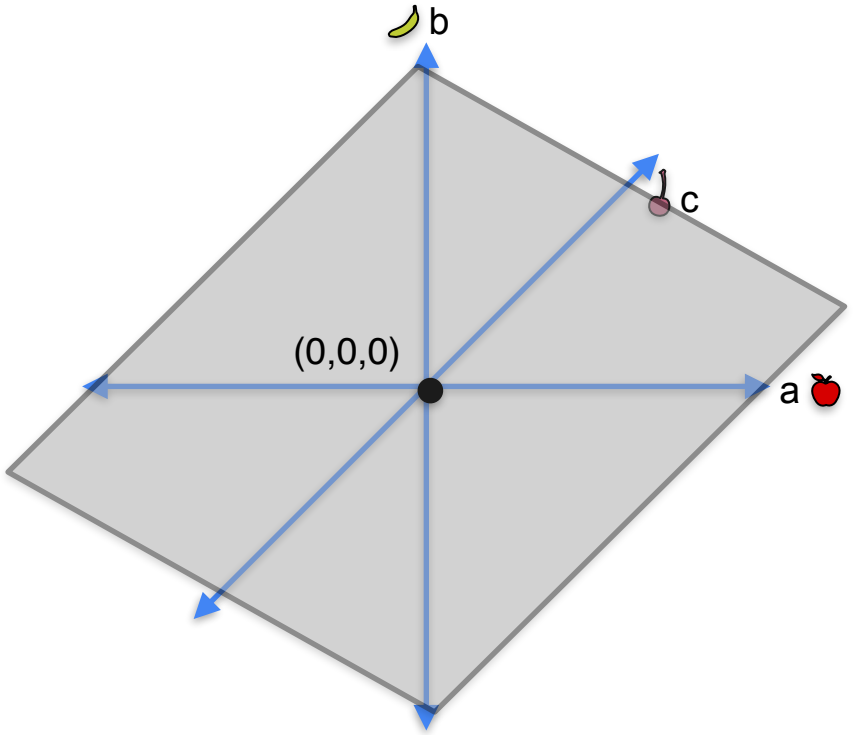

**System 1**

- $a + b + c = 0$
- $a + 2b + c = 0$
- $a + b + 2c = 0$

# System 1

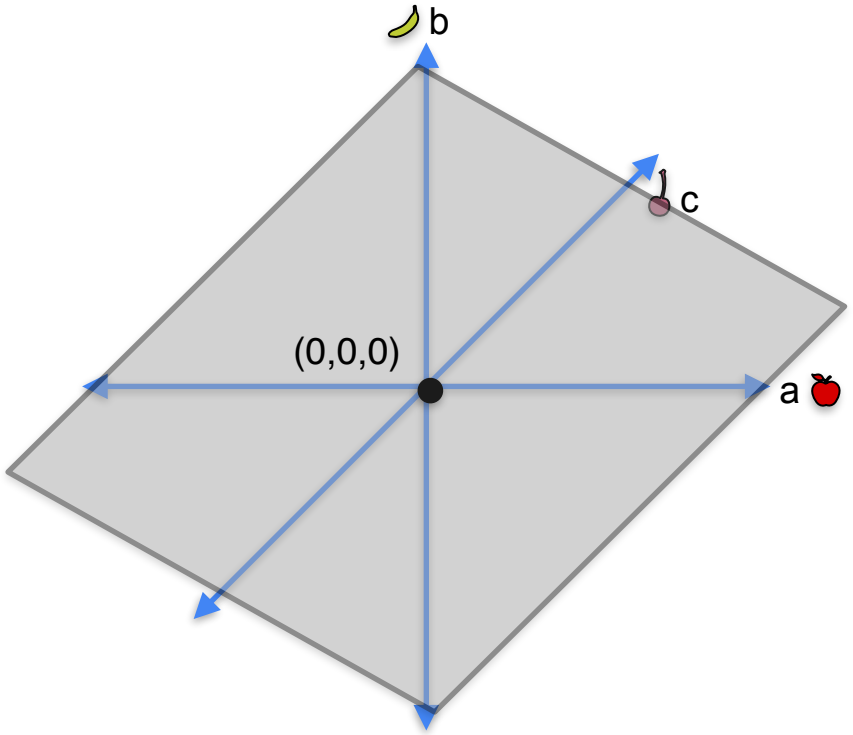

**System 1**

- $a + b + c = 0$
- $a + 2b + c = 0$
- $a + b + 2c = 0$

# System 1

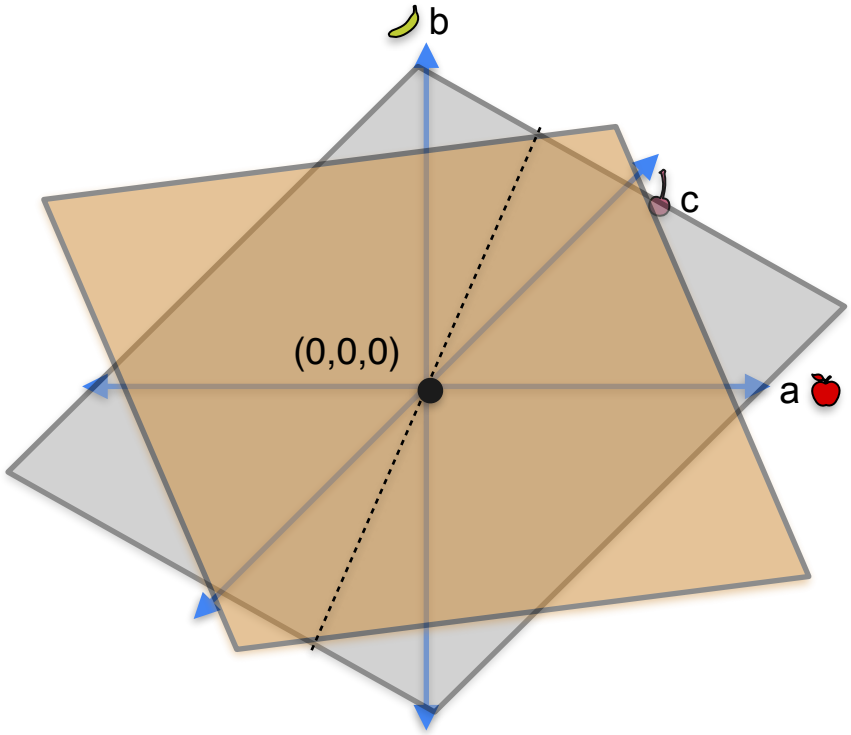

**System 1**

- $a + b + c = 0$
- $a + 2b + c = 0$
- $a + b + 2c = 0$

# System 1

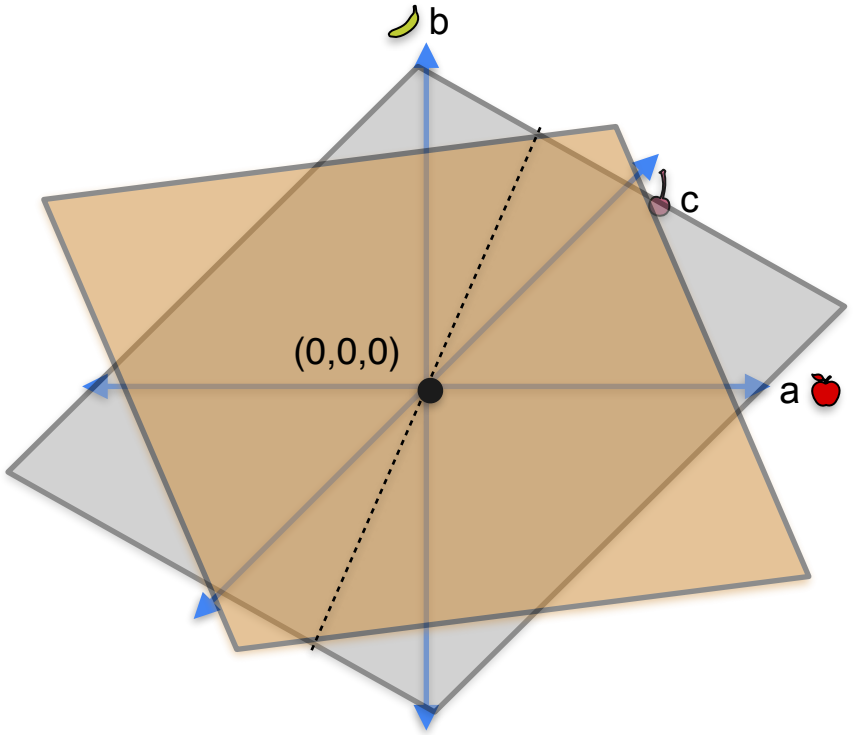

**System 1**

- $a + b + c = 0$
- $a + 2b + c = 0$
- $a + b + 2c = 0$

# System 1

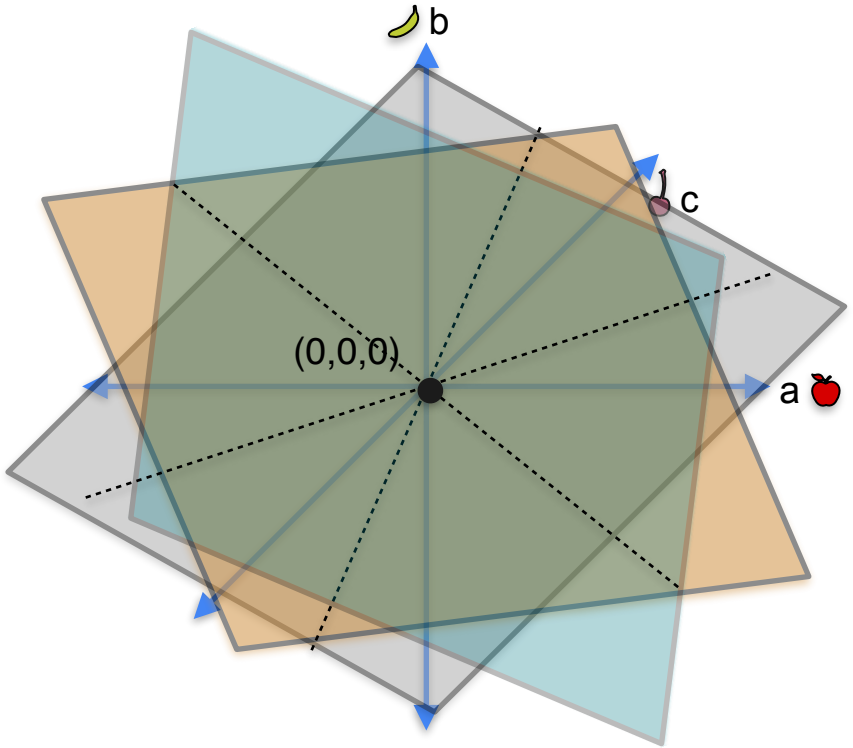

**System 1**

- $a + b + c = 0$
- $a + 2b + c = 0$
- $a + b + 2c = 0$

# System 2

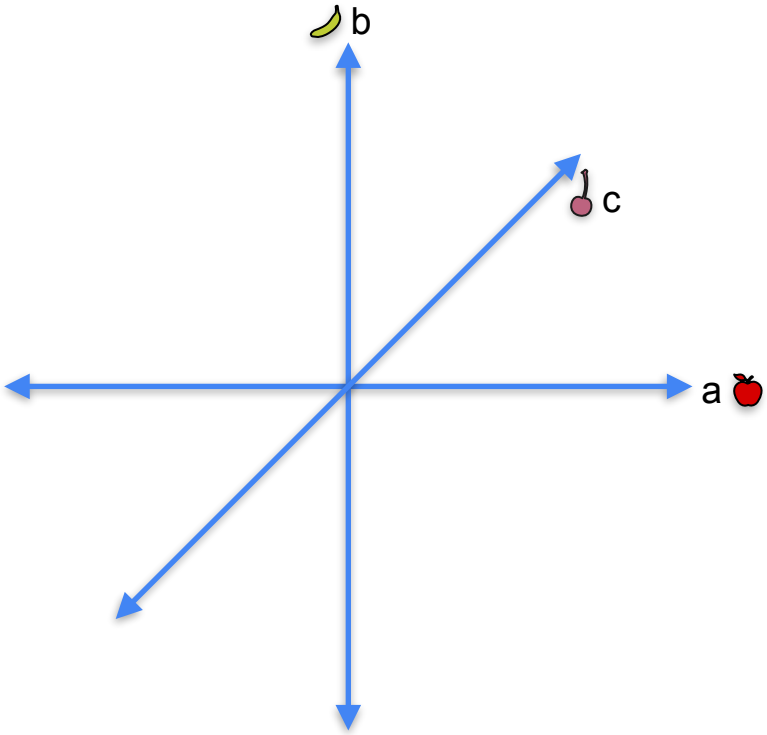

**System 2**

- $a + b + c = 0$
- $a + b + 2c = 0$
- $a + b + 3c = 0$

# System 2

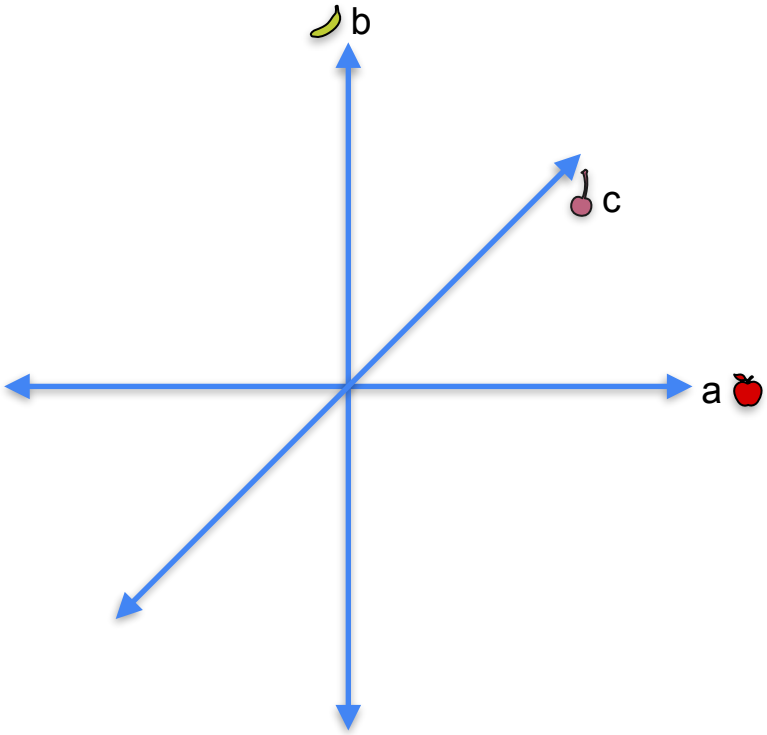

**System 2**

- $a + b + c = 0$
- $a + b + 2c = 0$
- $a + b + 3c = 0$

# System 2

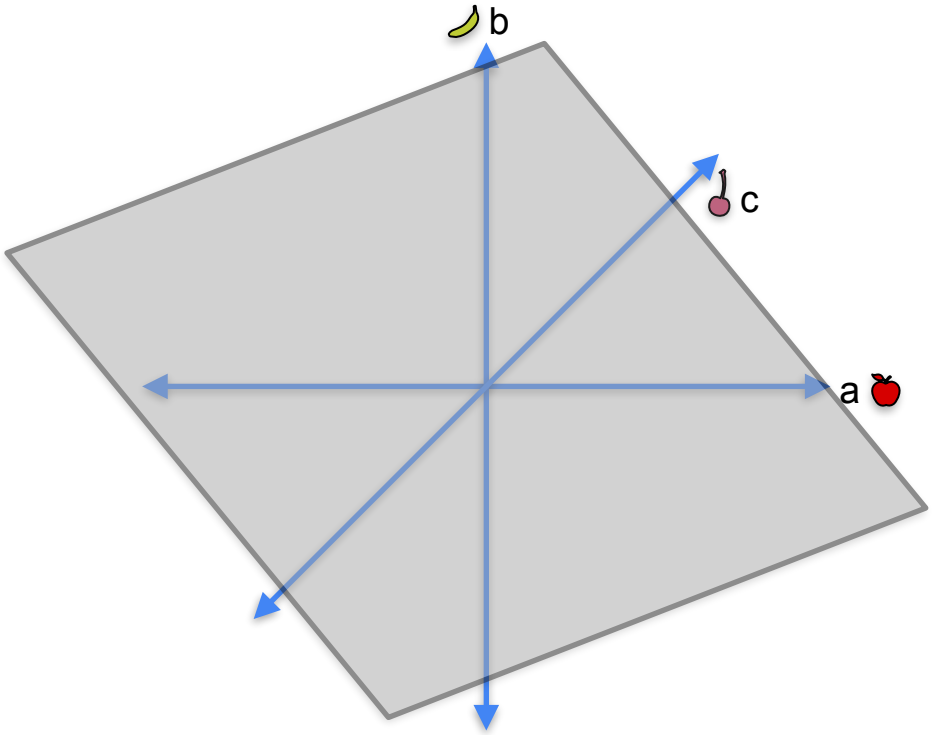

**System 2**

- $a + b + c = 0$
- $a + b + 2c = 0$
- $a + b + 3c = 0$

# System 2

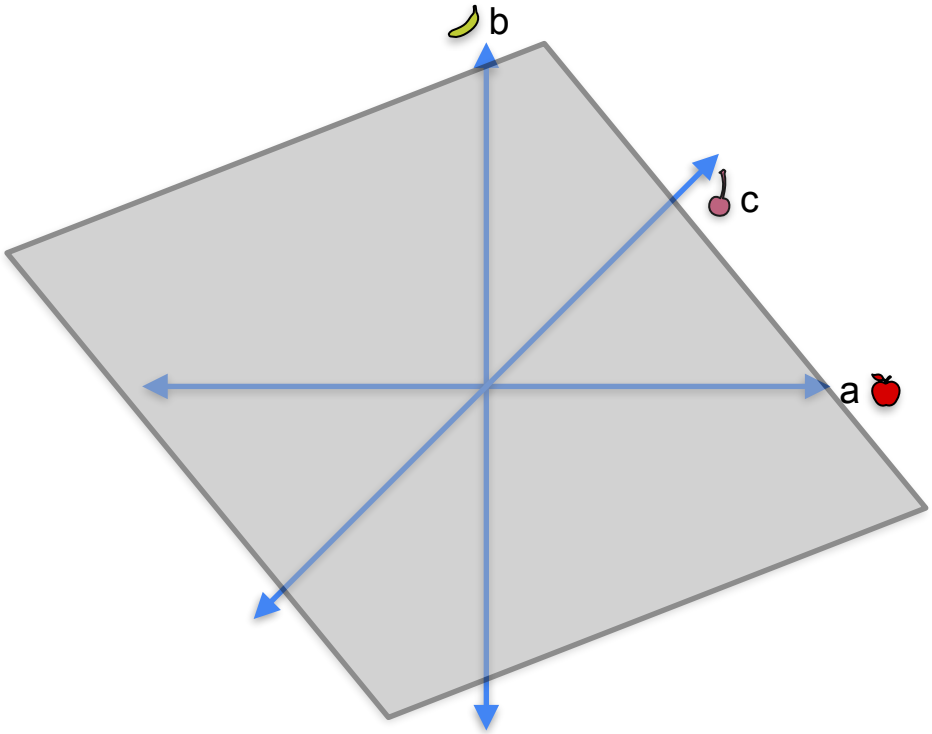

**System 2**

- $a + b + c = 0$
- $a + b + 2c = 0$
- $a + b + 3c = 0$

# System 2

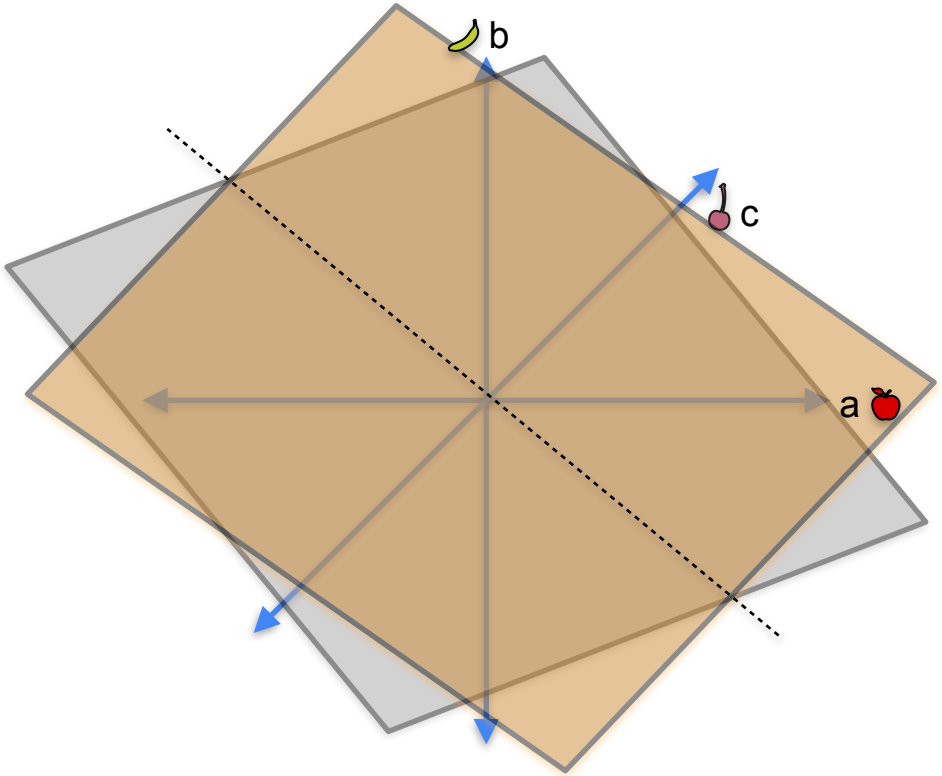

**System 2**

- $a + b + c = 0$
- $a + b + 2c = 0$
- $a + b + 3c = 0$

# System 2

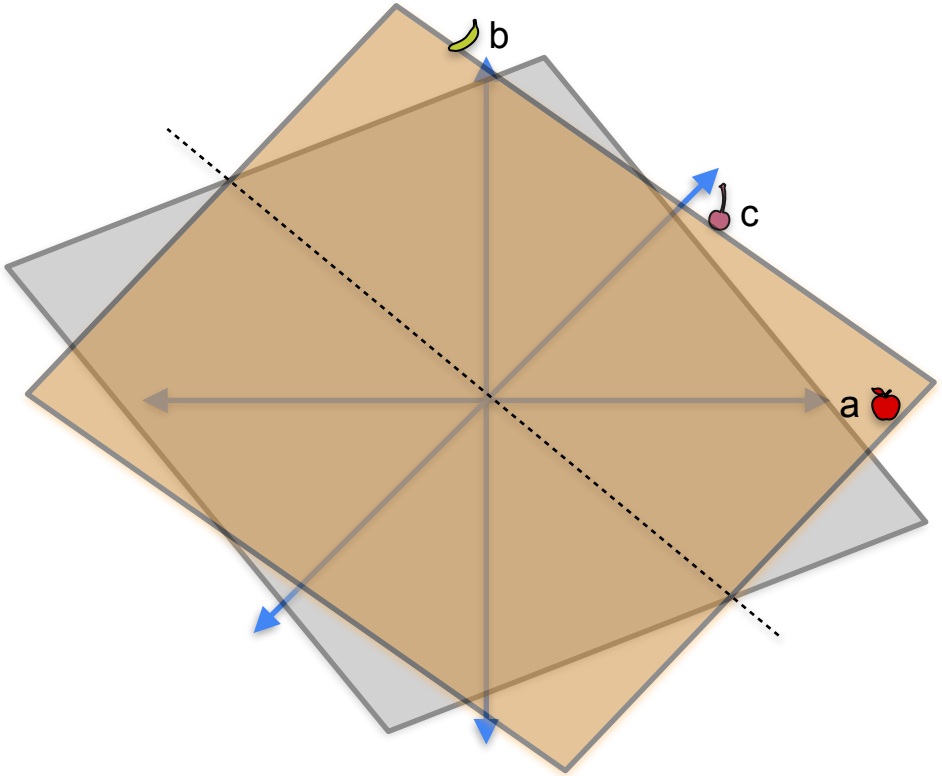

**System 2**

- $a + b + c = 0$
- $a + b + 2c = 0$
- $a + b + 3c = 0$

# System 2

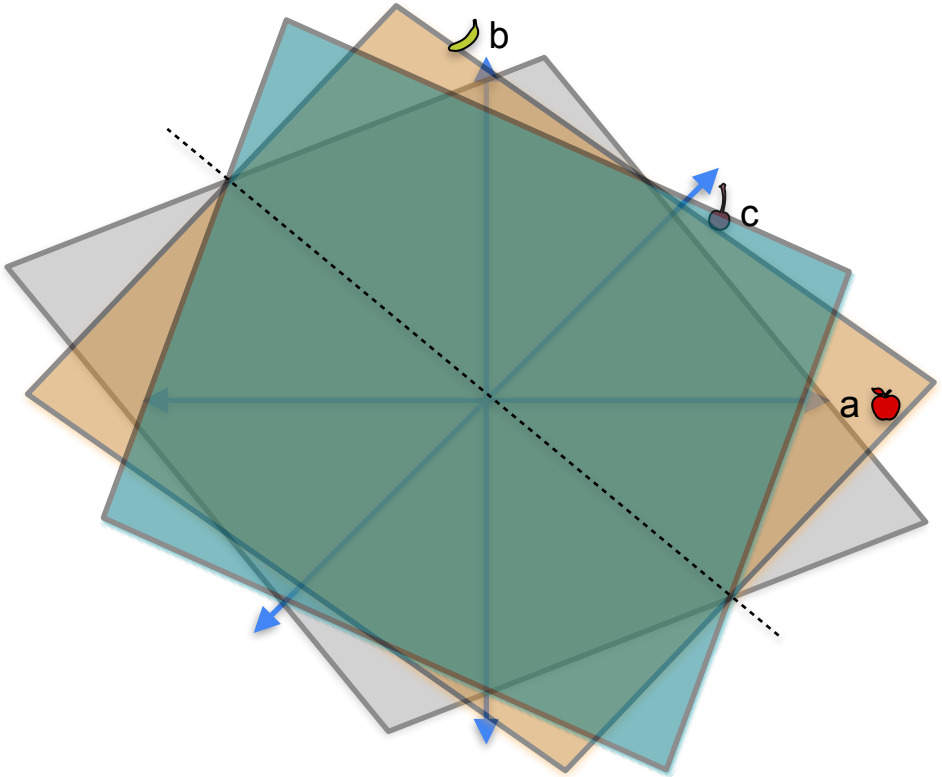

**System 2**

- $a + b + c = 0$
- $a + b + 2c = 0$
- $a + b + 3c = 0$

# System 2

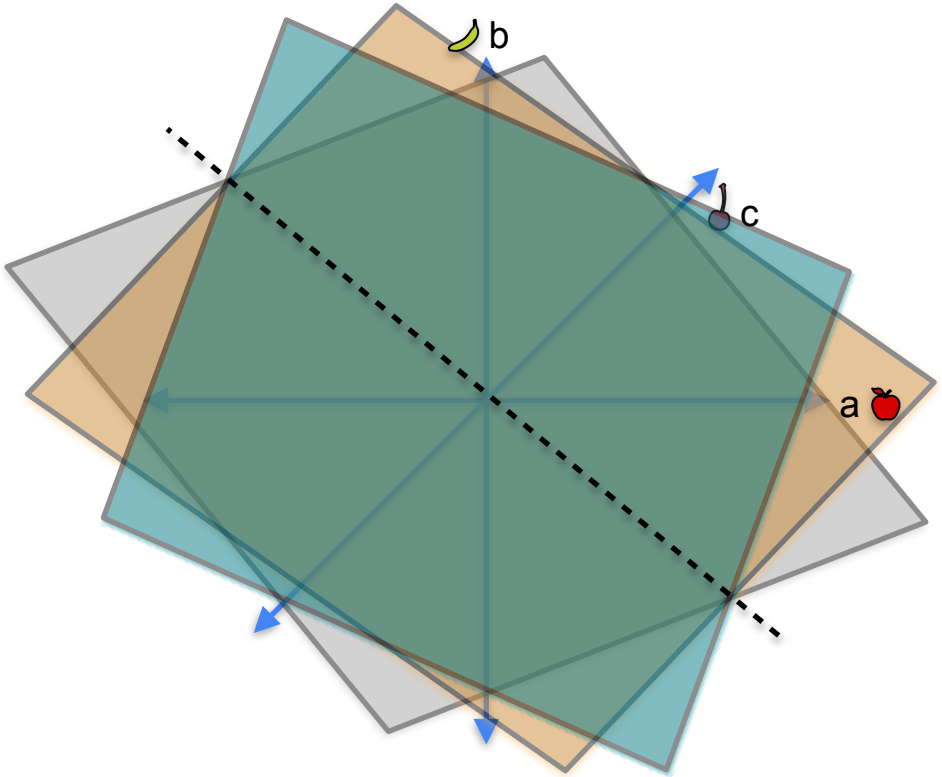

**System 2**

- $a + b + c = 0$
- $a + b + 2c = 0$
- $a + b + 3c = 0$

# System 3

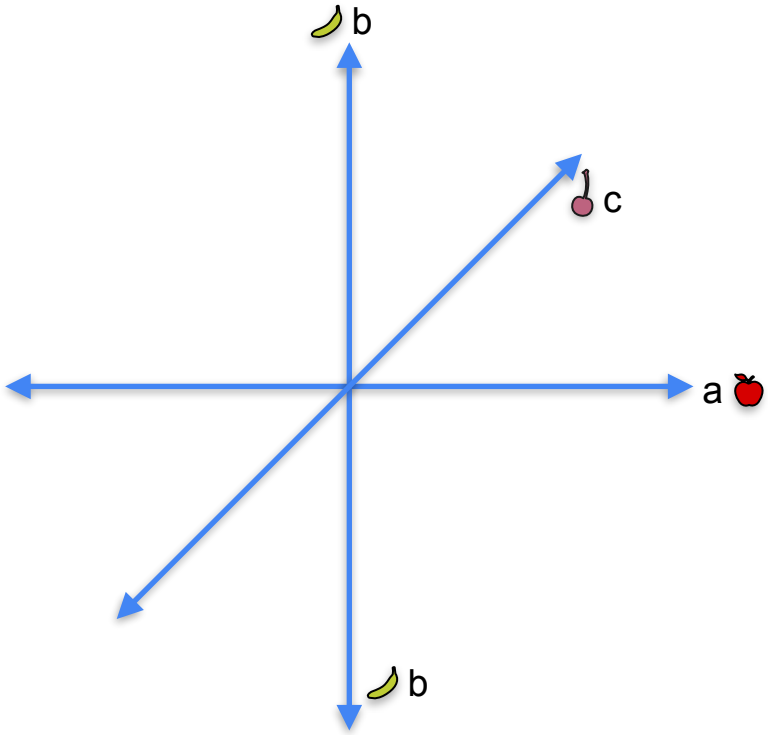

**System 3**

- $a + b + c = \mathbf{0}$
- $2a + 2b + 2c = \mathbf{0}$
- $3a + 3b + 3c = \mathbf{0}$

# System 3

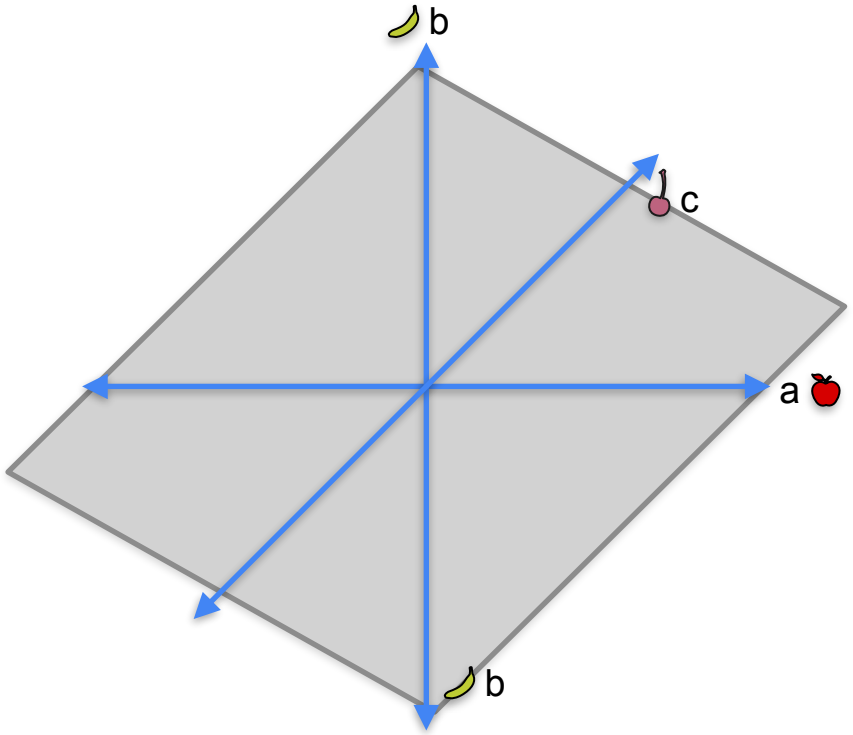

**System 3**

- $a + b + c = \mathbf{0}$
- $2a + 2b + 2c = \mathbf{0}$
- $3a + 3b + 3c = \mathbf{0}$

# System 3

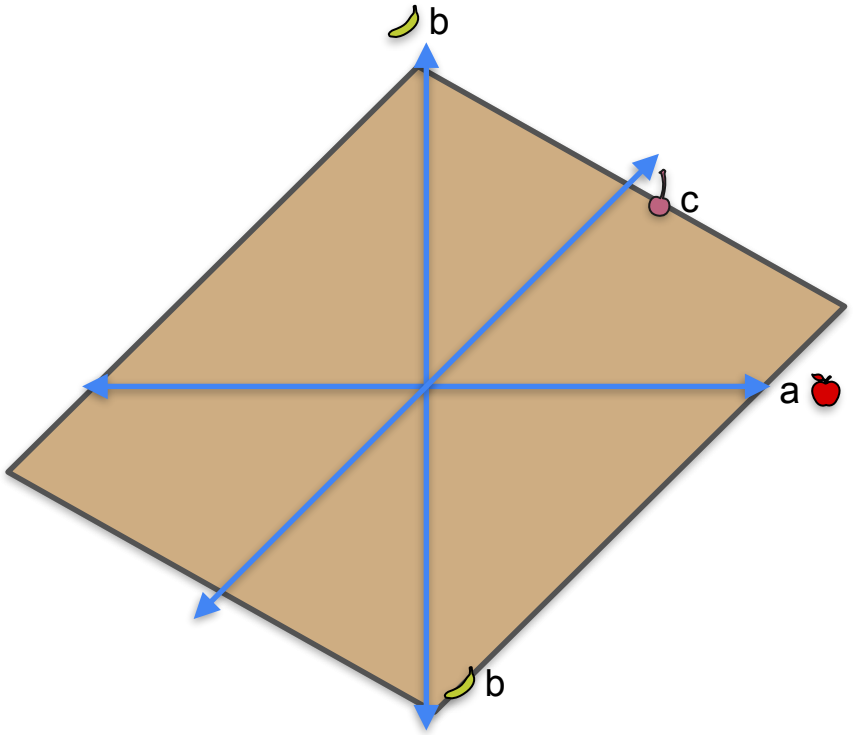

**System 3**

- $a + b + c = 0$
- $2a + 2b + 2c = 0$
- $3a + 3b + 3c = 0$

# System 3

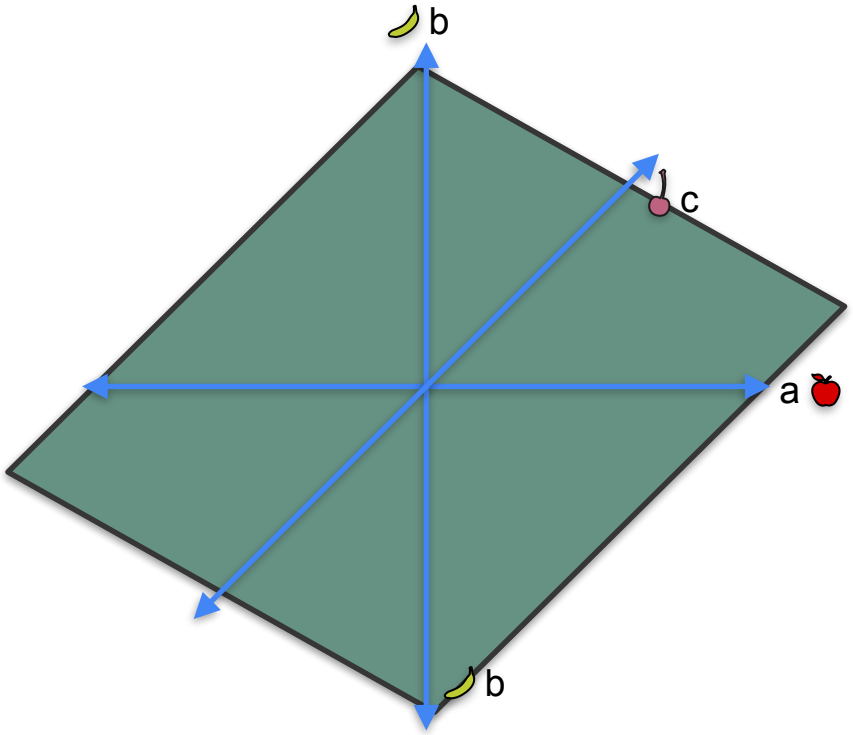

**System 3**

- $a + b + c = \mathbf{0}$
- $2a + 2b + 2c = \mathbf{0}$
- $3a + 3b + 3c = \mathbf{0}$

DeepLearning.AI

# System of Linear Equations

## Linear dependence and independence (3x3)

# Linear dependence and independence

$a = 1$
$b = 2$
$a + b = 3$

# Linear dependence and independence

$a = 1$
$b = 2$
$a + b = 3$

$a + 0b + 0c = 1$

# Linear dependence and independence

$a = 1$
$b = 2$
$a + b = 3$

$a + 0b + 0c = 1$
$0a + b + 0c = 2$

# Linear dependence and independence

$$a = 1$$
$$b = 2$$
$$a + b = 3$$

$$\begin{array}{rl} & a + 0b + 0c = 1 \\ + & 0a + b + 0c = 2 \\ \hline \end{array}$$

# Linear dependence and independence

$$a = 1$$
$$b = 2$$
$$a + b = 3$$

$$\begin{array}{rl} & a + 0b + 0c = 1 \\ + & 0a + b + 0c = 2 \\ \hline & a + b + 0c = 3 \end{array}$$

# Linear dependence and independence

$$a = 1$$
$$b = 2$$
$$a + b = 3$$

$$\begin{array}{rl} & a + 0b + 0c = 1 \\ + & 0a + b + 0c = 2 \\ \hline & a + b + 0c = 3 \end{array}$$

# Linear dependence and independence

$a = 1$
$b = 2$
$a + b = 3$

$$
\begin{array}{rl}
 & a + 0b + 0c = 1 \\
+ & 0a + b + 0c = 2 \\
\hline
 & a + b + 0c = 3
\end{array}
$$

| | | |
|---|---|---|
| 1 | 0 | 0 |
| 0 | 1 | 0 |
| 1 | 1 | 0 |

# Linear dependence and independence

$a = 1$
$b = 2$
$a + b = 3$

$$
\begin{array}{rl}
 & a + 0b + 0c = 1 \\
+ & 0a + b + 0c = 2 \\
\hline
 & a + b + 0c = 3
\end{array}
$$

| | | |
|---|---|---|
| 1 | 0 | 0 |
| 0 | 1 | 0 |
| 1 | 1 | 0 |

Row 1 + Row 2 = Row 3

# Linear dependence and independence

$$a = 1$$
$$b = 2$$
$$a + b = 3$$

$$\begin{array}{rl} & a + 0b + 0c = 1 \\ + & 0a + b + 0c = 2 \\ \hline & a + b + 0c = 3 \end{array}$$

| | | |
|---|---|---|
| 1 | 0 | 0 |
| 0 | 1 | 0 |
| 1 | 1 | 0 |

Row 1 + Row 2 = Row 3

Row 3 **depends** on rows 1 and 2

# Linear dependence and independence

$a = 1$
$b = 2$
$a + b = 3$

$$
\begin{array}{rl}
 & a + 0b + 0c = 1 \\
+ & 0a + b + 0c = 2 \\
\hline
 & a + b + 0c = 3
\end{array}
$$

| | | |
|---|---|---|
| 1 | 0 | 0 |
| 0 | 1 | 0 |
| 1 | 1 | 0 |

Row 1 + Row 2 = Row 3

Row 3 **depends** on rows 1 and 2

Rows are **linearly dependent**

# Linear dependence and independence

$a = 1$
$b = 2$
$a + b = 3$

$$
\begin{array}{rl}
 & a + 0b + 0c = 1 \\
+ & 0a + b + 0c = 2 \\
\hline
 & a + b + 0c = 3
\end{array}
$$

| | | |
|---|---|---|
| 1 | 0 | 0 |
| 0 | 1 | 0 |
| 1 | 1 | 0 |

Row 1 + Row 2 = Row 3

Row 3 **depends** on rows 1 and 2

Rows are **linearly dependent**

# Linear dependence and independence

$a = 1$
$b = 2$
$a + b = 3$

$$
\begin{array}{rl}
 & a + 0b + 0c = 1 \\
+ & 0a + b + 0c = 2 \\
\hline
 & a + b + 0c = 3
\end{array}
$$

| | | |
|---|---|---|
| 1 | 0 | 0 |
| 0 | 1 | 0 |
| 1 | 1 | 0 |

Row 1 + Row 2 = Row 3

Row 3 **depends** on rows 1 and 2

Rows are **linearly dependent**

# Linear dependence and independence

$a = 1$
$b = 2$
$a + b = 3$

$$
\begin{array}{rl}
 & a + 0b + 0c = 1 \\
+ & 0a + b + 0c = 2 \\
\hline
 & a + b + 0c = 3
\end{array}
$$

| | | |
|---|---|---|
| 1 | 0 | 0 |
| 0 | 1 | 0 |
| 1 | 1 | 0 |

Row 1 + Row 2 = Row 3

Row 3 **depends** on rows 1 and 2

Rows are **linearly dependent**

# Linear dependence and independence

$a + b + c = \mathbf{0}$
$2a + 2b + 2c = \mathbf{0}$
$3a + 3b + 3c = \mathbf{0}$

| | | |
|---|---|---|
| 1 | 1 | 1 |
| 2 | 2 | 2 |
| 3 | 3 | 3 |

# Linear dependence and independence

$a + b + c = 0$

$2a + 2b + 2c = 0$

$3a + 3b + 3c = 0$

$a + b + c = 0$

| | | |
|---|---|---|
| 1 | 1 | 1 |
| 2 | 2 | 2 |
| 3 | 3 | 3 |

# Linear dependence and independence

$$a + b + c = 0$$
$$2a + 2b + 2c = 0$$
$$3a + 3b + 3c = 0$$

$$a + b + c = 0$$
$$2a + 2b + 2c = 0$$

| | | |
|---|---|---|
| 1 | 1 | 1 |
| 2 | 2 | 2 |
| 3 | 3 | 3 |

# Linear dependence and independence

$$a + b + c = 0$$
$$2a + 2b + 2c = 0$$
$$3a + 3b + 3c = 0$$

$$\begin{array}{rl} & a + b + c = 0 \\ + & 2a + 2b + 2c = 0 \\ \hline \end{array}$$

| | | |
|---|---|---|
| 1 | 1 | 1 |
| 2 | 2 | 2 |
| 3 | 3 | 3 |

# Linear dependence and independence

$$a + b + c = 0$$
$$2a + 2b + 2c = 0$$
$$3a + 3b + 3c = 0$$

$$\begin{array}{rl} & a + b + c = 0 \\ + & 2a + 2b + 2c = 0 \\ \hline & 3a + 3b + 3c = 0 \end{array}$$

| | | |
|---|---|---|
| 1 | 1 | 1 |
| 2 | 2 | 2 |
| 3 | 3 | 3 |

# Linear dependence and independence

$$a + b + c = 0$$
$$2a + 2b + 2c = 0$$
$$3a + 3b + 3c = 0$$

$$\begin{array}{rl} & a + b + c = 0 \\ + & 2a + 2b + 2c = 0 \\ \hline & 3a + 3b + 3c = 0 \end{array}$$

| | | |
|---|---|---|
| 1 | 1 | 1 |
| 2 | 2 | 2 |
| 3 | 3 | 3 |

# Linear dependence and independence

$$a + b + c = 0$$
$$2a + 2b + 2c = 0$$
$$3a + 3b + 3c = 0$$

$$\begin{array}{rl} & a + b + c = 0 \\ + & 2a + 2b + 2c = 0 \\ \hline & 3a + 3b + 3c = 0 \end{array}$$

| | | |
|---|---|---|
| 1 | 1 | 1 |
| 2 | 2 | 2 |
| 3 | 3 | 3 |

Row 1 + Row 2 = Row 3

# Linear dependence and independence

$$a + b + c = 0$$
$$2a + 2b + 2c = 0$$
$$3a + 3b + 3c = 0$$

$$\begin{array}{rl} & a + b + c = 0 \\ + & 2a + 2b + 2c = 0 \\ \hline & 3a + 3b + 3c = 0 \end{array}$$

| | | |
|---|---|---|
| 1 | 1 | 1 |
| 2 | 2 | 2 |
| 3 | 3 | 3 |

Row 1 + Row 2 = Row 3

Row 3 **depends** on rows 1 and 2

# Linear dependence and independence

$$a + b + c = 0$$
$$2a + 2b + 2c = 0$$
$$3a + 3b + 3c = 0$$

$$\begin{array}{rl} & a + b + c = 0 \\ + & 2a + 2b + 2c = 0 \\ \hline & 3a + 3b + 3c = 0 \end{array}$$

| | | |
|---|---|---|
| 1 | 1 | 1 |
| 2 | 2 | 2 |
| 3 | 3 | 3 |

Row 1 + Row 2 = Row 3

Row 3 **depends** on rows 1 and 2

Rows are **linearly dependent**

# Linear dependence and independence

$$a + b + c = 0$$
$$a + b + 2c = 0$$
$$a + b + 3c = 0$$

| | | |
|---|---|---|
| 1 | 1 | 1 |
| 1 | 1 | 2 |
| 1 | 1 | 3 |

# Linear dependence and independence

$$a + b + c = 0$$
$$a + b + 2c = 0$$
$$a + b + 3c = 0$$

$$a + b + c = 0$$

| | | |
|---|---|---|
| 1 | 1 | 1 |
| 1 | 1 | 2 |
| 1 | 1 | 3 |

# Linear dependence and independence

$$a + b + c = 0$$
$$a + b + 2c = 0$$
$$a + b + 3c = 0$$

$$a + b + c = 0$$
$$a + b + 3c = 0$$

| | | |
|---|---|---|
| 1 | 1 | 1 |
| 1 | 1 | 2 |
| 1 | 1 | 3 |

# Linear dependence and independence

$$a + b + c = 0$$
$$a + b + 2c = 0$$
$$a + b + 3c = 0$$

$$\begin{array}{rl} & a + b + c = 0 \\ + & a + b + 3c = 0 \\ \hline \end{array}$$

| | | |
|---|---|---|
| 1 | 1 | 1 |
| 1 | 1 | 2 |
| 1 | 1 | 3 |

# Linear dependence and independence

$$a + b + c = 0$$
$$a + b + 2c = 0$$
$$a + b + 3c = 0$$

$$\begin{array}{rl} & a + b + c = 0 \\ + & a + b + 3c = 0 \\ \hline & 2a + 2b + 4c = 0 \end{array}$$

| | | |
|---|---|---|
| 1 | 1 | 1 |
| 1 | 1 | 2 |
| 1 | 1 | 3 |

# Linear dependence and independence

$$a + b + c = 0$$
$$a + b + 2c = 0$$
$$a + b + 3c = 0$$

$$\begin{array}{rl} & a + b + c = 0 \\ + & a + b + 3c = 0 \\ \hline & 2a + 2b + 4c = 0 \end{array}$$

$$\downarrow \div 2$$

| | | |
|---|---|---|
| 1 | 1 | 1 |
| 1 | 1 | 2 |
| 1 | 1 | 3 |

# Linear dependence and independence

$$a + b + c = 0$$
$$a + b + 2c = 0$$
$$a + b + 3c = 0$$

$$\begin{array}{rl} & a + b + c = 0 \\ + & a + b + 3c = 0 \\ \hline & 2a + 2b + 4c = 0 \end{array}$$

$$\downarrow \div 2$$

$$a + b + 2c = 0$$

| | | |
|---|---|---|
| 1 | 1 | 1 |
| 1 | 1 | 2 |
| 1 | 1 | 3 |

# Linear dependence and independence

$$a + b + c = 0$$
$$a + b + 2c = 0$$
$$a + b + 3c = 0$$

$$\begin{array}{rl} & a + b + c = 0 \\ + & a + b + 3c = 0 \\ \hline & 2a + 2b + 4c = 0 \end{array}$$

$$\div 2$$

$$a + b + 2c = 0$$

| | | |
|---|---|---|
| 1 | 1 | 1 |
| 1 | 1 | 2 |
| 1 | 1 | 3 |

# Linear dependence and independence

$$a + b + c = 0$$
$$a + b + 2c = 0$$
$$a + b + 3c = 0$$

$$\begin{array}{rl} & a + b + c = 0 \\ + & a + b + 3c = 0 \\ \hline & 2a + 2b + 4c = 0 \end{array}$$

$$\div 2$$

$$a + b + 2c = 0$$

| | | |
|---|---|---|
| 1 | 1 | 1 |
| 1 | 1 | 2 |
| 1 | 1 | 3 |

Average of Row 1 and Row 3 is Row 2
Row 2 **depends** on rows 1 and 3

# Linear dependence and independence

$$a + b + c = 0$$
$$a + b + 2c = 0$$
$$a + b + 3c = 0$$

$$\begin{array}{rl} & a + b + c = 0 \\ + & a + b + 3c = 0 \\ \hline & 2a + 2b + 4c = 0 \end{array}$$

$$\div 2$$

$$a + b + 2c = 0$$

| | | |
|---|---|---|
| 1 | 1 | 1 |
| 1 | 1 | 2 |
| 1 | 1 | 3 |

Average of Row 1 and Row 3 is Row 2

Row 2 **depends** on rows 1 and 3

Rows are **linearly dependent**

# Linear dependence and independence

$$a + b + c = 0$$
$$a + 2b + c = 0$$
$$a + b + 2c = 0$$

| | | |
|---|---|---|
| 1 | 1 | 1 |
| 1 | 2 | 1 |
| 1 | 1 | 2 |

# Linear dependence and independence

$a + b + c = 0$

$a + 2b + c = 0$ → No relations between equations

$a + b + 2c = 0$

| | | |
|---|---|---|
| 1 | 1 | 1 |
| 1 | 2 | 1 |
| 1 | 1 | 2 |

# Linear dependence and independence

$a + b + c = 0$
$a + 2b + c = 0$ → No relations between equations
$a + b + 2c = 0$

| | | |
|---|---|---|
| 1 | 1 | 1 |
| 1 | 2 | 1 |
| 1 | 1 | 2 |

No relations between rows

# Linear dependence and independence

$a + b + c = 0$
$a + 2b + c = 0$ → No relations between equations
$a + b + 2c = 0$

| | | |
|---|---|---|
| 1 | 1 | 1 |
| 1 | 2 | 1 |
| 1 | 1 | 2 |

No relations between rows

Rows are **linearly independent**

# Quiz: Linear dependence and independence

**Problem:** Determine if the following matrices have linearly dependent or independent rows

| | | |
|---|---|---|
| 1 | 0 | 1 |
| 0 | 1 | 0 |
| 3 | 2 | 3 |

| | | |
|---|---|---|
| 1 | 1 | 1 |
| 1 | 1 | 2 |
| 0 | 0 | -1 |

| | | |
|---|---|---|
| 1 | 1 | 1 |
| 0 | 2 | 2 |
| 0 | 0 | 3 |

| | | |
|---|---|---|
| 1 | 2 | 5 |
| 0 | 3 | -2 |
| 2 | 4 | 10 |

# Solution: Linear dependence and independence

**Problem:** Determine if the following matrices have linear dependent or independent rows

| | | |
|---|---|---|
| 1 | 0 | 1 |
| 0 | 1 | 0 |
| 3 | 2 | 3 |

| | | |
|---|---|---|
| 1 | 1 | 1 |
| 1 | 1 | 2 |
| 0 | 0 | -1 |

| | | |
|---|---|---|
| 1 | 1 | 1 |
| 0 | 2 | 2 |
| 0 | 0 | 3 |

| | | |
|---|---|---|
| 1 | 2 | 5 |
| 0 | 3 | -2 |
| 2 | 4 | 10 |

# Solution: Linear dependence and independence

**Problem:** Determine if the following matrices have linear dependent or independent rows

| | | |
|---|---|---|
| 1 | 0 | 1 |
| 0 | 1 | 0 |
| 3 | 2 | 3 |

| | | |
|---|---|---|
| 1 | 1 | 1 |
| 1 | 1 | 2 |
| 0 | 0 | -1 |

| | | |
|---|---|---|
| 1 | 1 | 1 |
| 0 | 2 | 2 |
| 0 | 0 | 3 |

| | | |
|---|---|---|
| 1 | 2 | 5 |
| 0 | 3 | -2 |
| 2 | 4 | 10 |

3Row1 + 2Row2 = Row3

**Dependent (singular)**

# Solution: Linear dependence and independence

**Problem:** Determine if the following matrices have linear dependent or independent rows

| | | |
|---|---|---|
| 1 | 0 | 1 |
| 0 | 1 | 0 |
| 3 | 2 | 3 |

3Row1 + 2Row2 = Row3

**Dependent (singular)**

| | | |
|---|---|---|
| 1 | 1 | 1 |
| 1 | 1 | 2 |
| 0 | 0 | -1 |

Row1 - Row2 = Row3

**Dependent (singular)**

| | | |
|---|---|---|
| 1 | 1 | 1 |
| 0 | 2 | 2 |
| 0 | 0 | 3 |

| | | |
|---|---|---|
| 1 | 2 | 5 |
| 0 | 3 | -2 |
| 2 | 4 | 10 |

# Solution: Linear dependence and independence

**Problem:** Determine if the following matrices have linear dependent or independent rows

| | | |
|---|---|---|
| 1 | 0 | 1 |
| 0 | 1 | 0 |
| 3 | 2 | 3 |

3Row1 + 2Row2 = Row3

**Dependent (singular)**

| | | |
|---|---|---|
| 1 | 1 | 1 |
| 1 | 1 | 2 |
| 0 | 0 | -1 |

Row1 - Row2 = Row3

**Dependent (singular)**

| | | |
|---|---|---|
| 1 | 1 | 1 |
| 0 | 2 | 2 |
| 0 | 0 | 3 |

No relations

**Independent (Non-singular)**

| | | |
|---|---|---|
| 1 | 2 | 5 |
| 0 | 3 | -2 |
| 2 | 4 | 10 |

# Solution: Linear dependence and independence

**Problem:** Determine if the following matrices have linear dependent or independent rows

| | | |
|---|---|---|
| 1 | 0 | 1 |
| 0 | 1 | 0 |
| 3 | 2 | 3 |

3Row1 + 2Row2 = Row3

**Dependent (singular)**

| | | |
|---|---|---|
| 1 | 1 | 1 |
| 1 | 1 | 2 |
| 0 | 0 | -1 |

Row1 - Row2 = Row3

**Dependent (singular)**

| | | |
|---|---|---|
| 1 | 1 | 1 |
| 0 | 2 | 2 |
| 0 | 0 | 3 |

No relations

**Independent (Non-singular)**

| | | |
|---|---|---|
| 1 | 2 | 5 |
| 0 | 3 | -2 |
| 2 | 4 | 10 |

2Row1 = Row3

**Dependent (singular)**

DeepLearning.AI

# System of Linear Equations

## The determinant (3x3)

# Diagonals in a 3x3 matrix

# Diagonals in a 3x3 matrix

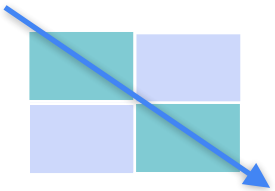

# Diagonals in a 3x3 matrix

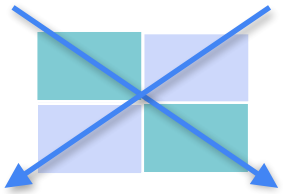

# Diagonals in a 3x3 matrix

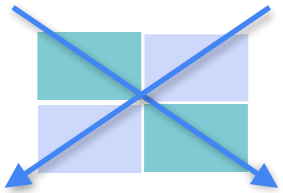

# Diagonals in a 3x3 matrix

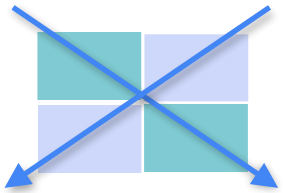

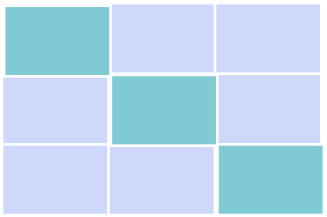

# Diagonals in a 3x3 matrix

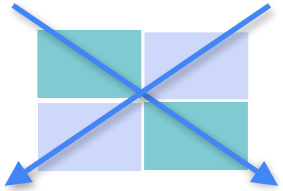

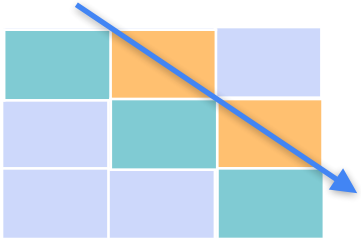

# Diagonals in a 3x3 matrix

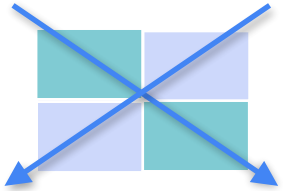

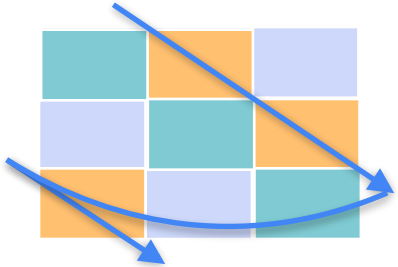

# Diagonals in a 3x3 matrix

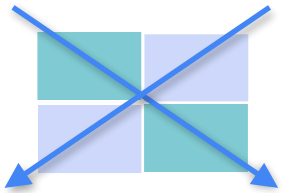

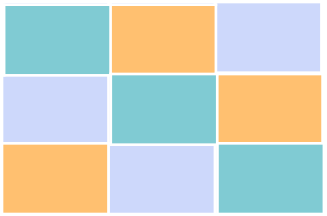

# Diagonals in a 3x3 matrix

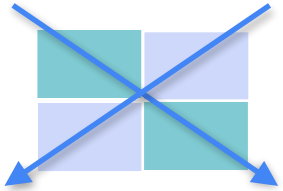

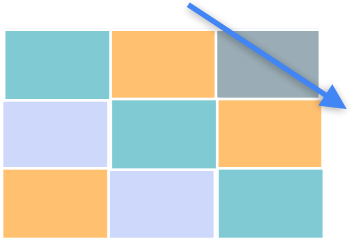

# Diagonals in a 3x3 matrix

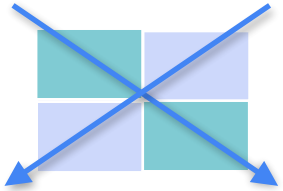

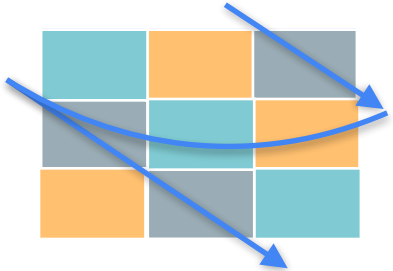

# Diagonals in a 3x3 matrix

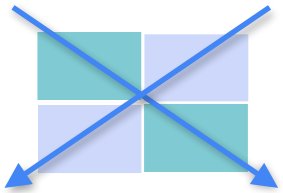

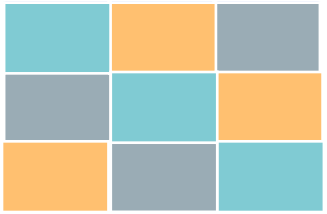

# Determinant

# Determinant

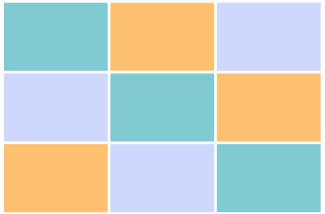

Add

# Determinant

Add

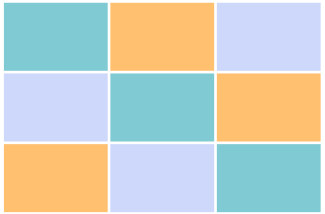

Subtract

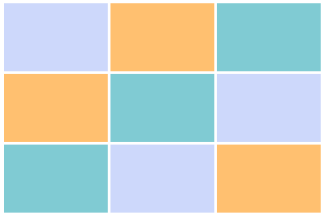

# The determinant

| | | |
|---|---|---|
| 1 | 1 | 1 |
| 1 | 2 | 1 |
| 1 | 1 | 2 |

# The determinant

| | | |
|---|---|---|
| 1 | 1 | 1 |
| 1 | 2 | 1 |
| 1 | 1 | 2 |

# The determinant

| | | |
|---|---|---|
| 1 | 1 | 1 |
| 1 | 2 | 1 |
| 1 | 1 | 2 |

| | | |
|---|---|---|
| 1 | | |
| | 2 | |
| | | 2 |

$$+ \quad 1 \cdot 2 \cdot 2$$

# The determinant

| | | |
|---|---|---|
| 1 | 1 | 1 |
| 1 | 2 | 1 |
| 1 | 1 | 2 |

| | | |
|---|---|---|
| 1 | | |
| | 2 | |
| | | 2 |

$$+ \quad 1 \cdot 2 \cdot 2$$

# The determinant

| | | |
|---|---|---|
| 1 | 1 | 1 |
| 1 | 2 | 1 |
| 1 | 1 | 2 |

| | | |
|---|---|---|
| 1 | | |
| | 2 | |
| | | 2 |

$$+ \; 1 \cdot 2 \cdot 2$$

| | | |
|---|---|---|
| | | 1 |
| | 1 | |
| 1 | | |

$$+ \; 1 \cdot 1 \cdot 1$$

# The determinant

| | | |
|---|---|---|
| 1 | 1 | 1 |
| 1 | 2 | 1 |
| 1 | 1 | 2 |

| | | |
|---|---|---|
| 1 | | |
| | 2 | |
| | | 2 |

$$+ \; 1 \cdot 2 \cdot 2$$

| | | |
|---|---|---|
| | | 1 |
| | | 1 |
| 1 | | |

$$+ \; 1 \cdot 1 \cdot 1$$

# The determinant

| | | |
|---|---|---|
| 1 | 1 | 1 |
| 1 | 2 | 1 |
| 1 | 1 | 2 |

| | | |
|---|---|---|
| 1 | | |
| | 2 | |
| | | 2 |

$+ \; 1 \cdot 2 \cdot 2$

| | | |
|---|---|---|
| | 1 | |
| | | 1 |
| 1 | | |

$+ \; 1 \cdot 1 \cdot 1$

| | | |
|---|---|---|
| | | 1 |
| 1 | | |
| | 1 | |

$+ \; 1 \cdot 1 \cdot 1$

# The determinant

| | | |
|---|---|---|
| 1 | 1 | 1 |
| 1 | 2 | 1 |
| 1 | 1 | 2 |

| | | |
|---|---|---|
| 1 | | |
| | 2 | |
| | | 2 |

$$+ \; 1 \cdot 2 \cdot 2$$

| | | |
|---|---|---|
| | 1 | |
| | | 1 |
| 1 | | |

$$+ \; 1 \cdot 1 \cdot 1$$

| | | |
|---|---|---|
| | | 1 |
| 1 | | |
| | 1 | |

$$+ \; 1 \cdot 1 \cdot 1$$

# The determinant

| | | |
|---|---|---|
| 1 | 1 | 1 |
| 1 | 2 | 1 |
| 1 | 1 | 2 |

| | | |
|---|---|---|
| 1 | | |
| | 2 | |
| | | 2 |

$$+ \; 1 \cdot 2 \cdot 2$$

| | | |
|---|---|---|
| | 1 | |
| | | 1 |
| 1 | | |

$$+ \; 1 \cdot 1 \cdot 1$$

| | | |
|---|---|---|
| | | 1 |
| 1 | | |
| | 1 | |

$$+ \; 1 \cdot 1 \cdot 1$$

| | | |
|---|---|---|
| | | 1 |
| | 2 | |
| 1 | | |

$$- \; 1 \cdot 2 \cdot 1$$

# The determinant

| | | |
|---|---|---|
| 1 | 1 | 1 |
| 1 | 2 | 1 |
| 1 | 1 | 2 |

| | | |
|---|---|---|
| 1 | | |
| | 2 | |
| | | 2 |

$$+ \; 1 \cdot 2 \cdot 2$$

| | | |
|---|---|---|
| | 1 | |
| | | 1 |
| 1 | | |

$$+ \; 1 \cdot 1 \cdot 1$$

| | | |
|---|---|---|
| | | 1 |
| 1 | | |
| | 1 | |

$$+ \; 1 \cdot 1 \cdot 1$$

| | | |
|---|---|---|
| | | 1 |
| | 2 | |
| 1 | | |

$$- \; 1 \cdot 2 \cdot 1$$

# The determinant

| | | |
|---|---|---|
| 1 | 1 | 1 |
| 1 | 2 | 1 |
| 1 | 1 | 2 |

| | | |
|---|---|---|
| 1 | | |
| | 2 | |
| | | 2 |

$$+ \; 1 \cdot 2 \cdot 2$$

| | | |
|---|---|---|
| | 1 | |
| | | 1 |
| 1 | | |

$$+ \; 1 \cdot 1 \cdot 1$$

| | | |
|---|---|---|
| | | 1 |
| 1 | | |
| | 1 | |

$$+ \; 1 \cdot 1 \cdot 1$$

| | | |
|---|---|---|
| | | 1 |
| | 2 | |
| 1 | | |

$$- \; 1 \cdot 2 \cdot 1$$

| | | |
|---|---|---|
| 1 | | |
| | | 1 |
| | 1 | |

$$- \; 1 \cdot 1 \cdot 1$$

# The determinant

| | | |
|---|---|---|
| 1 | 1 | 1 |
| 1 | 2 | 1 |
| 1 | 1 | 2 |

| | | |
|---|---|---|
| 1 | | |
| | 2 | |
| | | 2 |

$$+ \; 1 \cdot 2 \cdot 2$$

| | | |
|---|---|---|
| | 1 | |
| | | 1 |
| 1 | | |

$$+ \; 1 \cdot 1 \cdot 1$$

| | | |
|---|---|---|
| | | 1 |
| 1 | | |
| | 1 | |

$$+ \; 1 \cdot 1 \cdot 1$$

| | | |
|---|---|---|
| | | 1 |
| | 2 | |
| 1 | | |

$$- \; 1 \cdot 2 \cdot 1$$

| | | |
|---|---|---|
| 1 | | |
| | | 1 |
| | 1 | |

$$- \; 1 \cdot 1 \cdot 1$$

# The determinant

| | | |
|---|---|---|
| 1 | 1 | 1 |
| 1 | 2 | 1 |
| 1 | 1 | 2 |

| | | |
|---|---|---|
| 1 | | |
| | 2 | |
| | | 2 |

$$+\ 1 \cdot 2 \cdot 2$$

| | | |
|---|---|---|
| | 1 | |
| | | 1 |
| 1 | | |

$$+\ 1 \cdot 1 \cdot 1$$

| | | |
|---|---|---|
| | | 1 |
| 1 | | |
| | 1 | |

$$+\ 1 \cdot 1 \cdot 1$$

| | | |
|---|---|---|
| | | 1 |
| | 2 | |
| 1 | | |

$$-\ 1 \cdot 2 \cdot 1$$

| | | |
|---|---|---|
| 1 | | |
| | | 1 |
| | 1 | |

$$-\ 1 \cdot 1 \cdot 1$$

| | | |
|---|---|---|
| | 1 | |
| 1 | | |
| | | 2 |

$$-\ 1 \cdot 1 \cdot 2$$

# The determinant

| | | |
|---|---|---|
| 1 | 1 | 1 |
| 1 | 2 | 1 |
| 1 | 1 | 2 |

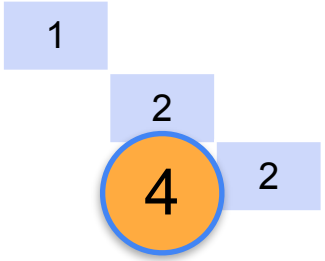


$$+\ 1 \cdot 2 \cdot 2$$

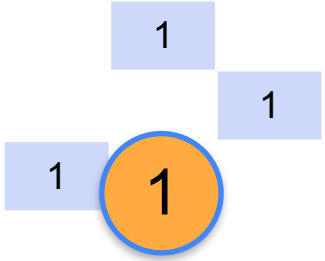


$$+\ 1 \cdot 1 \cdot 1$$

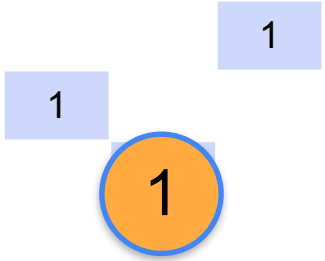


$$+\ 1 \cdot 1 \cdot 1$$

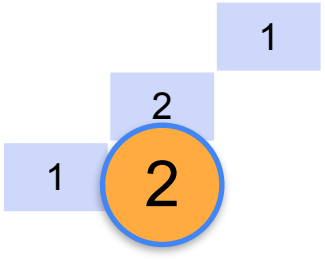


$$-\ 1 \cdot 2 \cdot 1$$

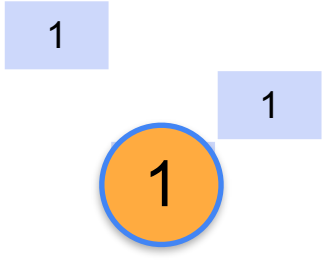


$$-\ 1 \cdot 1 \cdot 1$$

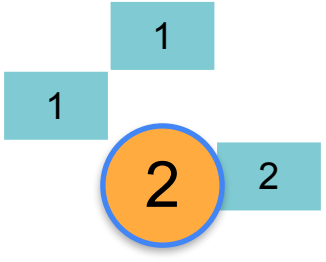


$$-\ 1 \cdot 1 \cdot 2$$

# The determinant

| | | |
|---|---|---|
| 1 | 1 | 1 |
| 1 | 2 | 1 |
| 1 | 1 | 2 |

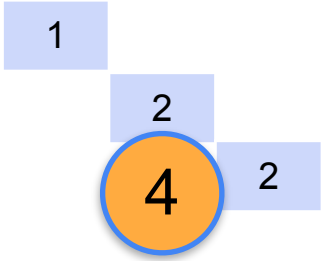


$+ \; 1 \cdot 2 \cdot 2$

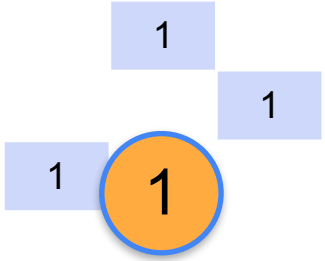


$+ \; 1 \cdot 1 \cdot 1$

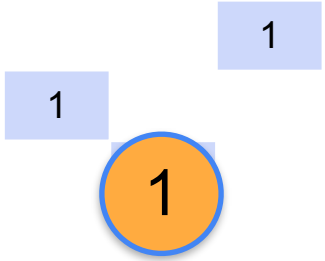


$+ \; 1 \cdot 1 \cdot 1$

Det = 4+1+1
-2-1-2

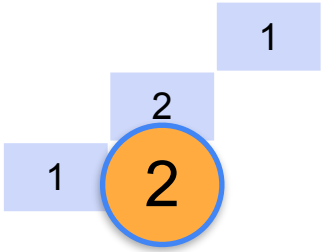


$- \; 1 \cdot 2 \cdot 1$

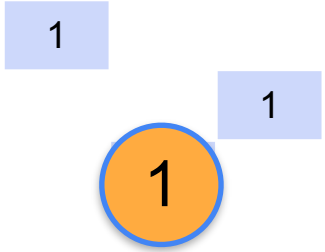


$- \; 1 \cdot 1 \cdot 1$

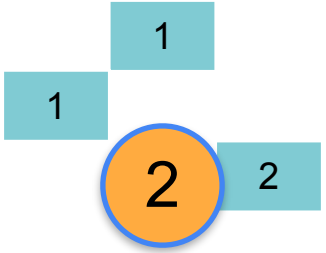


$- \; 1 \cdot 1 \cdot 2$

# The determinant

| | | |
|---|---|---|
| 1 | 1 | 1 |
| 1 | 2 | 1 |
| 1 | 1 | 2 |

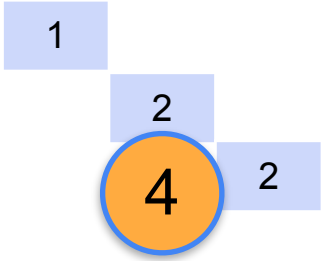


$+ \; 1 \cdot 2 \cdot 2$

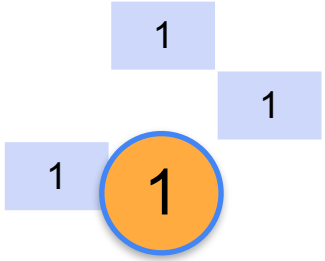


$+ \; 1 \cdot 1 \cdot 1$

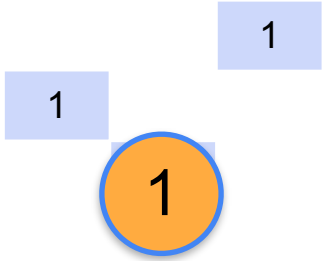


$+ \; 1 \cdot 1 \cdot 1$

Det = 4+1+1
-2-1-2

= 1

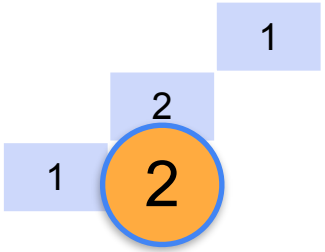


$- \; 1 \cdot 2 \cdot 1$

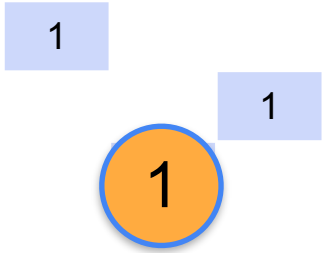


$- \; 1 \cdot 1 \cdot 1$

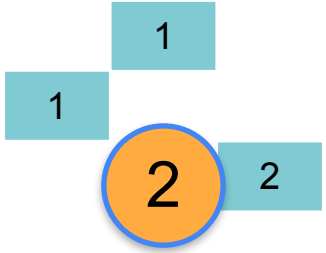


$- \; 1 \cdot 1 \cdot 2$

# Quiz: Determinants

**Problem:** Find the determinant of the following matrices (from the previous quiz). Verify that those with determinant 0 are precisely the singular matrices.

| | | |
|---|---|---|
| 1 | 0 | 1 |
| 0 | 1 | 0 |
| 3 | 3 | 3 |

| | | |
|---|---|---|
| 1 | 1 | 1 |
| 1 | 1 | 2 |
| 0 | 0 | -1 |

| | | |
|---|---|---|
| 1 | 1 | 1 |
| 0 | 2 | 2 |
| 0 | 0 | 3 |

| | | |
|---|---|---|
| 1 | 2 | 5 |
| 0 | 3 | -2 |
| 2 | 4 | 10 |

# Solution: Determinants

**Problem:** Find the determinant of the following matrices (from the previous quiz). Verify that those with determinant 0 are precisely the singular matrices.

| | | |
|---|---|---|
| 1 | 0 | 1 |
| 0 | 1 | 0 |
| 3 | 3 | 3 |

| | | |
|---|---|---|
| 1 | 1 | 1 |
| 1 | 1 | 2 |
| 0 | 0 | -1 |

| | | |
|---|---|---|
| 1 | 1 | 1 |
| 0 | 2 | 2 |
| 0 | 0 | 3 |

| | | |
|---|---|---|
| 1 | 2 | 5 |
| 0 | 3 | -2 |
| 2 | 4 | 10 |

# Solution: Determinants

**Problem:** Find the determinant of the following matrices (from the previous quiz). Verify that those with determinant 0 are precisely the singular matrices.

| | | |
|---|---|---|
| 1 | 0 | 1 |
| 0 | 1 | 0 |
| 3 | 3 | 3 |

| | | |
|---|---|---|
| 1 | 1 | 1 |
| 1 | 1 | 2 |
| 0 | 0 | -1 |

| | | |
|---|---|---|
| 1 | 1 | 1 |
| 0 | 2 | 2 |
| 0 | 0 | 3 |

| | | |
|---|---|---|
| 1 | 2 | 5 |
| 0 | 3 | -2 |
| 2 | 4 | 10 |

Determinant = 0

**Singular**

# Solution: Determinants

**Problem:** Find the determinant of the following matrices (from the previous quiz). Verify that those with determinant 0 are precisely the singular matrices.

| | | |
|---|---|---|
| 1 | 0 | 1 |
| 0 | 1 | 0 |
| 3 | 3 | 3 |

Determinant = 0

**Singular**

| | | |
|---|---|---|
| 1 | 1 | 1 |
| 1 | 1 | 2 |
| 0 | 0 | -1 |

Determinant = 0

**Singular**

| | | |
|---|---|---|
| 1 | 1 | 1 |
| 0 | 2 | 2 |
| 0 | 0 | 3 |

| | | |
|---|---|---|
| 1 | 2 | 5 |
| 0 | 3 | -2 |
| 2 | 4 | 10 |

# Solution: Determinants

**Problem:** Find the determinant of the following matrices (from the previous quiz). Verify that those with determinant 0 are precisely the singular matrices.

| | | |
|---|---|---|
| 1 | 0 | 1 |
| 0 | 1 | 0 |
| 3 | 3 | 3 |

Determinant = 0

**Singular**

| | | |
|---|---|---|
| 1 | 1 | 1 |
| 1 | 1 | 2 |
| 0 | 0 | -1 |

Determinant = 0

**Singular**

| | | |
|---|---|---|
| 1 | 1 | 1 |
| 0 | 2 | 2 |
| 0 | 0 | 3 |

Determinant = 6

**Non-singular**

| | | |
|---|---|---|
| 1 | 2 | 5 |
| 0 | 3 | -2 |
| 2 | 4 | 10 |

# Solution: Determinants

**Problem:** Find the determinant of the following matrices (from the previous quiz). Verify that those with determinant 0 are precisely the singular matrices.

| | | |
|---|---|---|
| 1 | 0 | 1 |
| 0 | 1 | 0 |
| 3 | 3 | 3 |

Determinant = 0

**Singular**

| | | |
|---|---|---|
| 1 | 1 | 1 |
| 1 | 1 | 2 |
| 0 | 0 | -1 |

Determinant = 0

**Singular**

| | | |
|---|---|---|
| 1 | 1 | 1 |
| 0 | 2 | 2 |
| 0 | 0 | 3 |

Determinant = 6

**Non-singular**

| | | |
|---|---|---|
| 1 | 2 | 5 |
| 0 | 3 | -2 |
| 2 | 4 | 10 |

Determinant = 0

**Singular**

# The determinant

| | | |
|---|---|---|
| 1 | 1 | 1 |
| 0 | 2 | 2 |
| 0 | 0 | 3 |

Det = 6+0+0-0-0-0

= 6

# The determinant

| | | |
|---|---|---|
| 1 | 1 | 1 |
| 0 | 2 | 2 |
| 0 | 0 | 3 |

| | | |
|---|---|---|
| 1 | | |
| | 2 | |
| | | 3 |

$$+ \quad 1 \cdot 2 \cdot 3$$

Det = 6+0+0-0-0-0

= 6

# The determinant

| | | |
|---|---|---|
| 1 | 1 | 1 |
| 0 | 2 | 2 |
| 0 | 0 | 3 |

| | | |
|---|---|---|
| 1 | | |
| | 2 | |
| | | 3 |

$$+ \; 1 \cdot 2 \cdot 3$$

| | | |
|---|---|---|
| | 1 | |
| | | 2 |
| 0 | | |

$$+ \; 1 \cdot 2 \cdot 0$$

Det = 6+0+0-0-0-0

= 6

# The determinant

| | | |
|---|---|---|
| 1 | 1 | 1 |
| 0 | 2 | 2 |
| 0 | 0 | 3 |

| | | |
|---|---|---|
| 1 | | |
| | 2 | |
| | | 3 |

$+ \; 1 \cdot 2 \cdot 3$

| | | |
|---|---|---|
| | 1 | |
| | | 2 |
| 0 | | |

$+ \; 1 \cdot 2 \cdot 0$

| | | |
|---|---|---|
| | | 1 |
| 0 | | |
| | 0 | |

$+ \; 1 \cdot 0 \cdot 0$

Det = 6+0+0-0-0-0

= 6

# The determinant

| | | |
|---|---|---|
| 1 | 1 | 1 |
| 0 | 2 | 2 |
| 0 | 0 | 3 |

| | | |
|---|---|---|
| 1 | | |
| | 2 | |
| | | 3 |

$$+\ 1 \cdot 2 \cdot 3$$

| | | |
|---|---|---|
| | 1 | |
| | | 2 |
| 0 | | |

$$+\ 1 \cdot 2 \cdot 0$$

| | | |
|---|---|---|
| | | 1 |
| 0 | | |
| | 0 | |

$$+\ 1 \cdot 0 \cdot 0$$

Det = 6+0+0-0-0-0

= 6

| | | |
|---|---|---|
| | | 1 |
| | 2 | |
| 0 | | |

$$-\ 1 \cdot 2 \cdot 0$$

# The determinant

| | | |
|---|---|---|
| 1 | 1 | 1 |
| 0 | 2 | 2 |
| 0 | 0 | 3 |

| | | |
|---|---|---|
| 1 | | |
| | 2 | |
| | | 3 |

$$+\ 1 \cdot 2 \cdot 3$$

| | | |
|---|---|---|
| | 1 | |
| | | 2 |
| 0 | | |

$$+\ 1 \cdot 2 \cdot 0$$

| | | |
|---|---|---|
| | | 1 |
| 0 | | |
| | 0 | |

$$+\ 1 \cdot 0 \cdot 0$$

Det = 6+0+0-0-0-0

= 6

| | | |
|---|---|---|
| | | 1 |
| | 2 | |
| 0 | | |

$$-\ 1 \cdot 2 \cdot 0$$

| | | |
|---|---|---|
| 1 | | |
| | | 2 |
| | 0 | |

$$-\ 1 \cdot 2 \cdot 0$$

# The determinant

| | | |
|---|---|---|
| 1 | 1 | 1 |
| 0 | 2 | 2 |
| 0 | 0 | 3 |

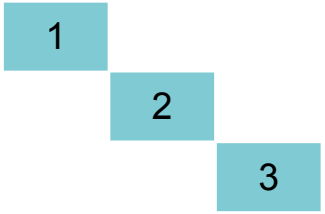


$$+\ 1 \cdot 2 \cdot 3$$

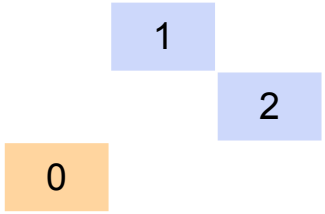


$$+\ 1 \cdot 2 \cdot 0$$

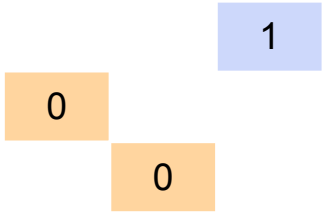


$$+\ 1 \cdot 0 \cdot 0$$

Det = 6+0+0-0-0-0

= 6

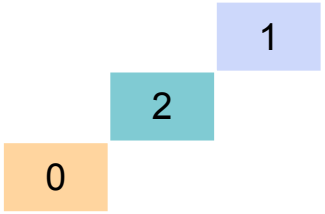


$$-\ 1 \cdot 2 \cdot 0$$

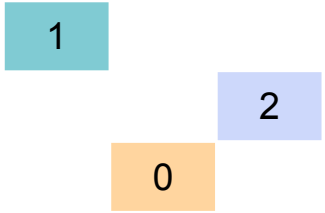


$$-\ 1 \cdot 2 \cdot 0$$

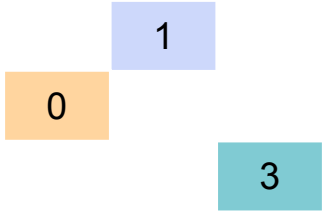


$$-\ 1 \cdot 0 \cdot 3$$

# The determinant

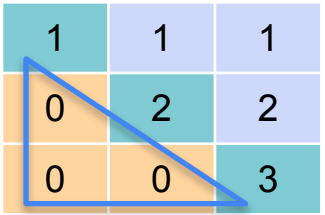


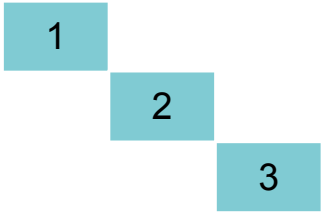


$$+\ 1 \cdot 2 \cdot 3$$

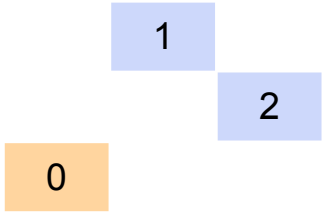


$$+\ 1 \cdot 2 \cdot 0$$

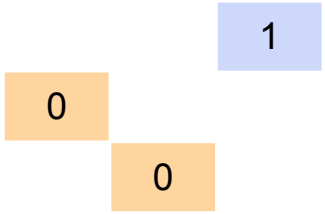


$$+\ 1 \cdot 0 \cdot 0$$

Det = 6+0+0-0-0-0

= 6

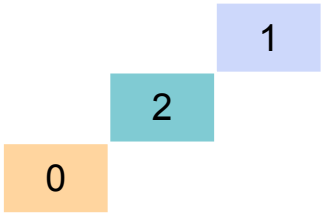


$$-\ 1 \cdot 2 \cdot 0$$

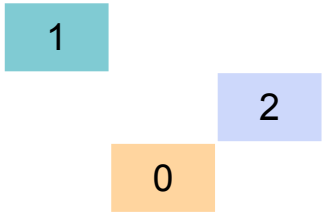


$$-\ 1 \cdot 2 \cdot 0$$

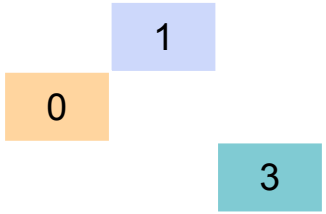


$$-\ 1 \cdot 0 \cdot 3$$

# The determinant

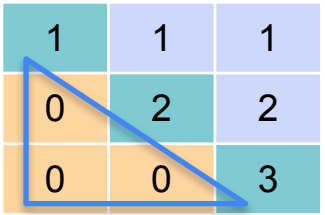


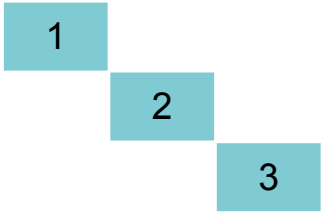


$+ \; 1 \cdot 2 \cdot 3$

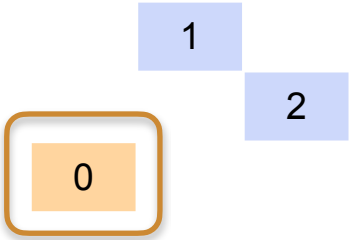


$+ \; 1 \cdot 2 \cdot 0$

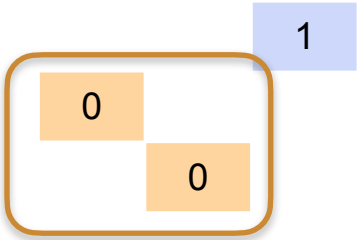


$+ \; 1 \cdot 0 \cdot 0$

Det = 6+0+0-0-0-0

= 6

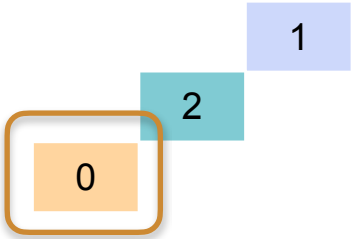


$- \; 1 \cdot 2 \cdot 0$

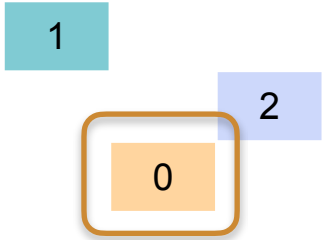


$- \; 1 \cdot 2 \cdot 0$

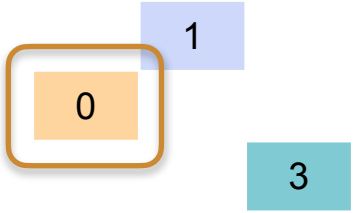


$- \; 1 \cdot 0 \cdot 3$

# The determinant

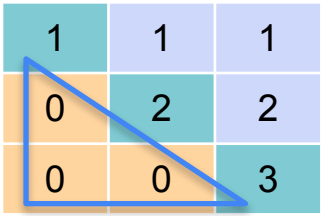


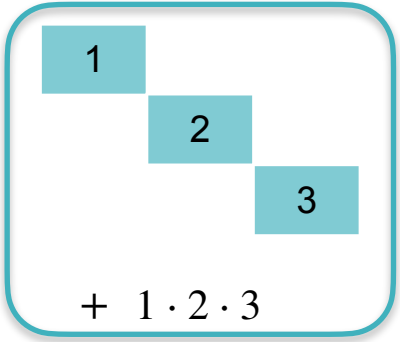


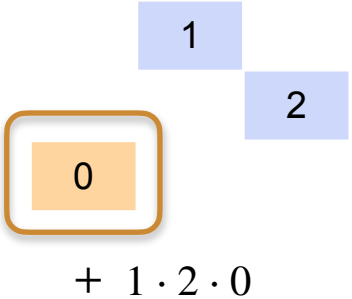


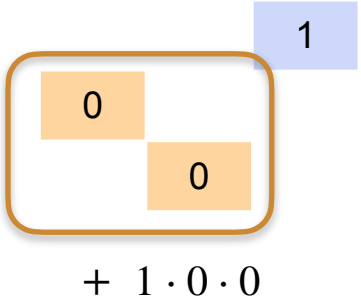


Det = 6+0+0-0-0-0

= 6

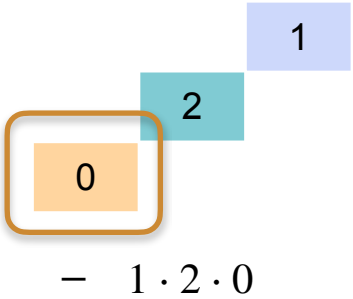


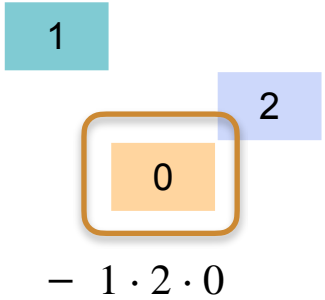


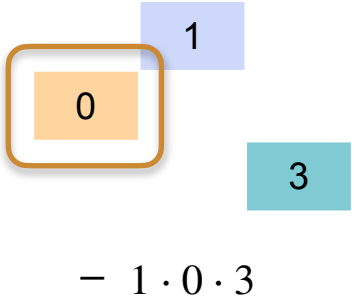

# The determinant

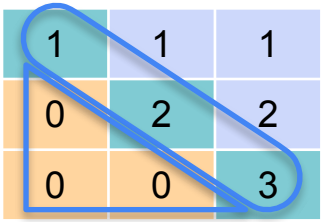


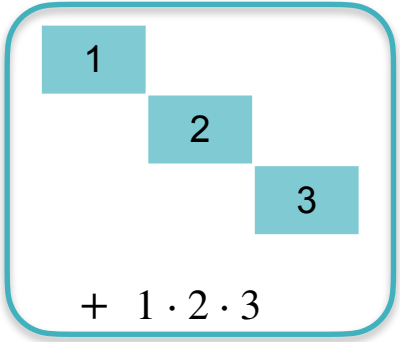


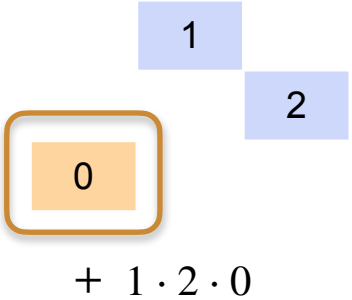


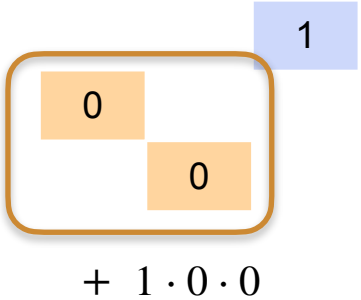


Det = 6+0+0-0-0-0

= 6

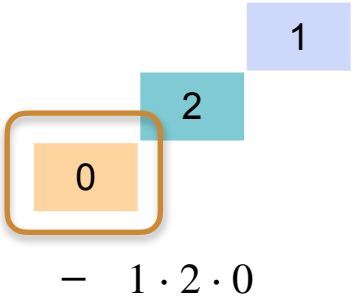


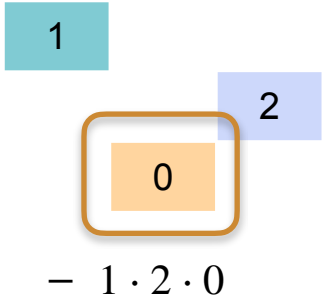


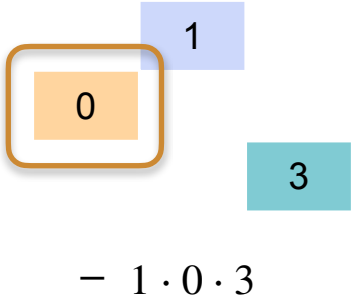

# The determinant

| | | |
|---|---|---|
| 1 | 1 | 1 |
| 0 | 2 | 2 |
| 0 | 0 | 0 |

# The determinant

| | | |
|---|---|---|
| 1 | 1 | 1 |
| 0 | 2 | 2 |
| 0 | 0 | 0 |

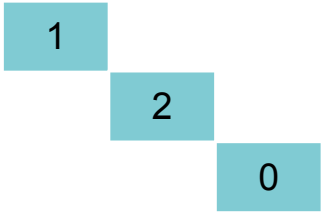


$$+\ 1 \cdot 2 \cdot 0$$

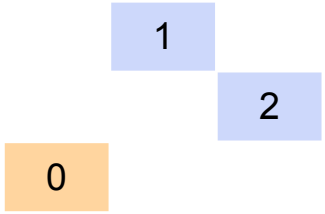


$$+\ 1 \cdot 2 \cdot 0$$

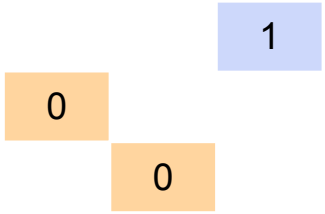


$$+\ 1 \cdot 0 \cdot 0$$

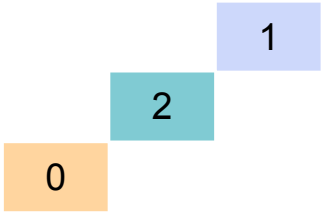


$$-\ 1 \cdot 2 \cdot 0$$

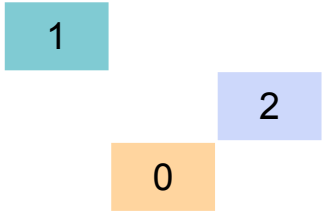


$$-\ 1 \cdot 2 \cdot 0$$

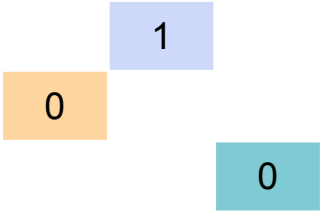


$$-\ 1 \cdot 0 \cdot 0$$

# The determinant

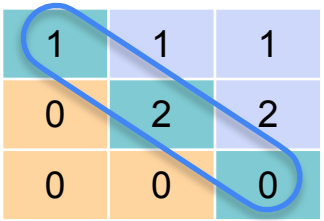


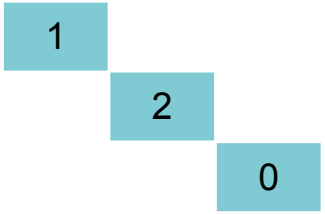


$$+\ 1 \cdot 2 \cdot 0$$

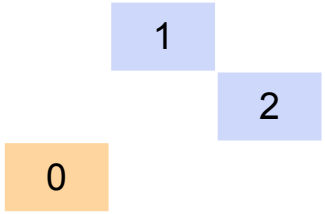


$$+\ 1 \cdot 2 \cdot 0$$

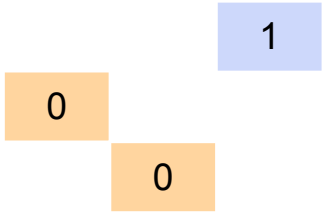


$$+\ 1 \cdot 0 \cdot 0$$

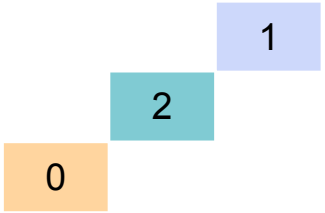


$$-\ 1 \cdot 2 \cdot 0$$

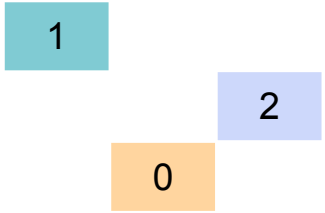


$$-\ 1 \cdot 2 \cdot 0$$

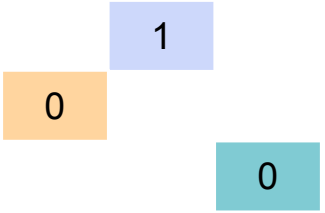


$$-\ 1 \cdot 0 \cdot 0$$

# The determinant

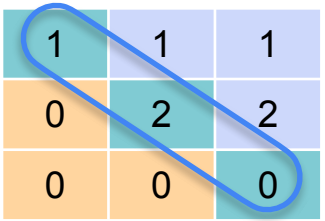


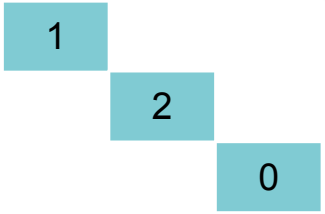


$+ \; 1 \cdot 2 \cdot 0$

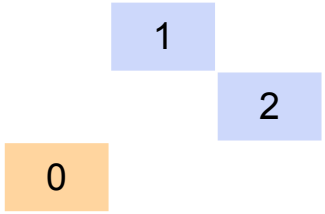


$+ \; 1 \cdot 2 \cdot 0$

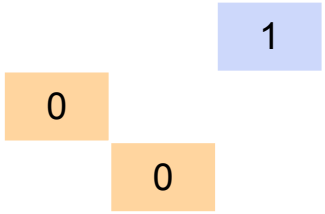


$+ \; 1 \cdot 0 \cdot 0$

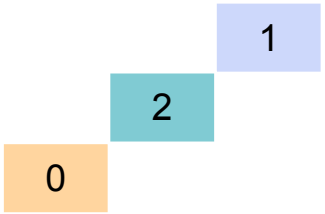


$- \; 1 \cdot 2 \cdot 0$

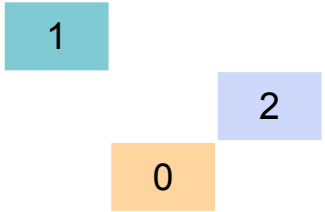


$- \; 1 \cdot 2 \cdot 0$

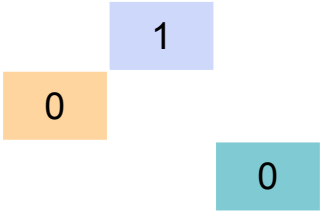


$- \; 1 \cdot 0 \cdot 0$

# The determinant

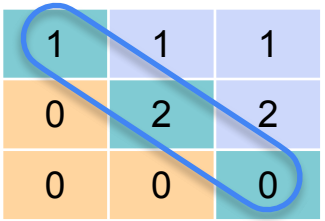


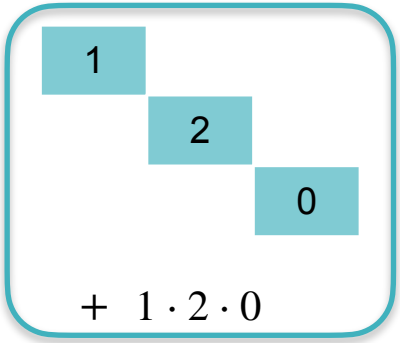


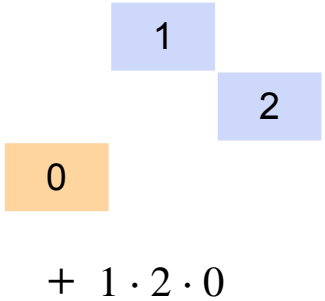


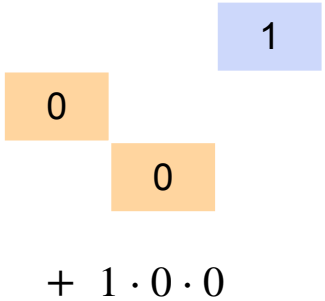


Det = 0+0+0-0-0-0

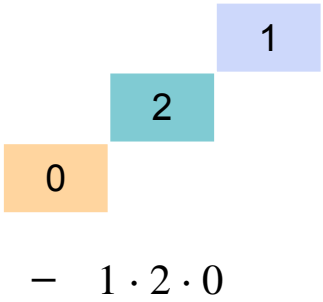


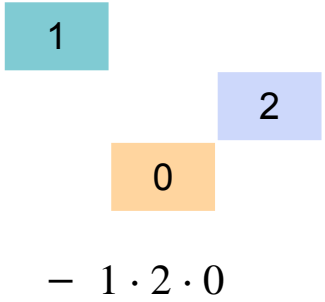


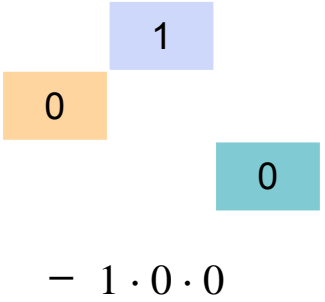

# The determinant

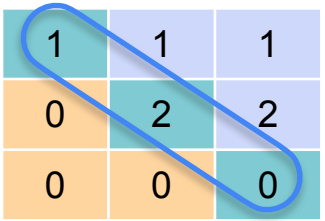


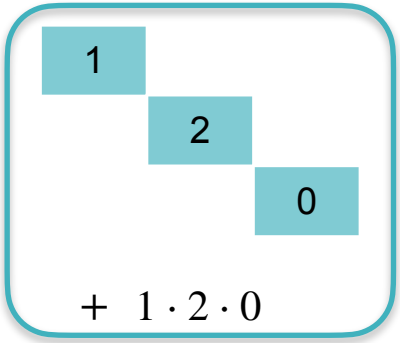


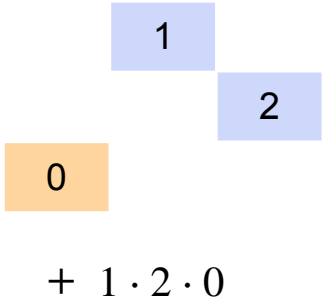


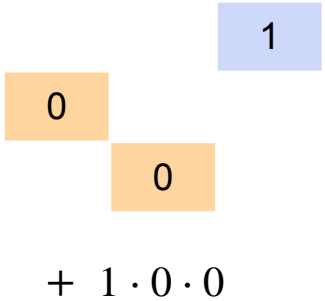

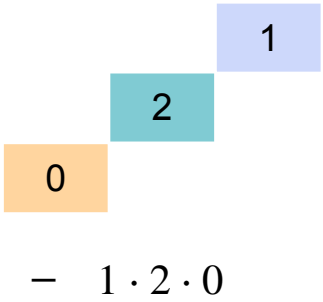

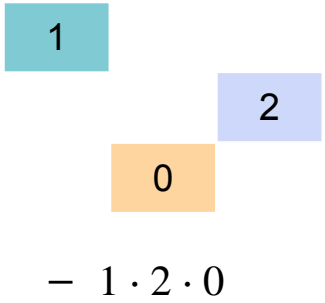

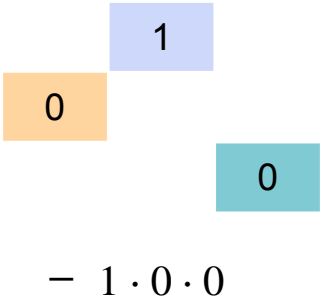

Det = 0+0+0-0-0-0

= 0

DeepLearning.AI

# System of Linear Equations

## Conclusion