BOOK 3

TEST

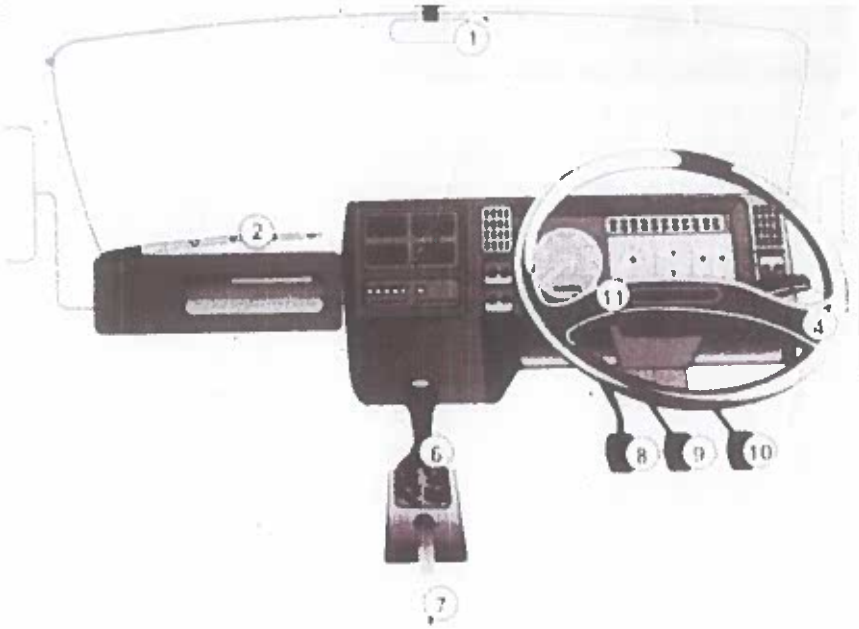

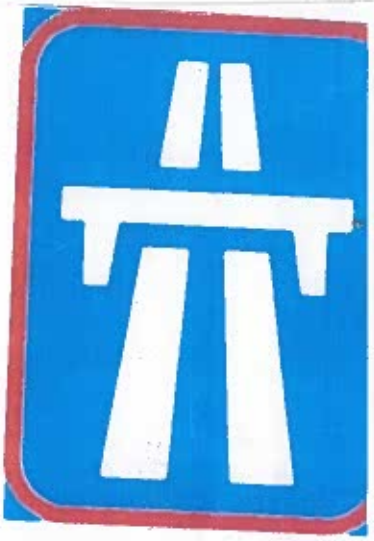

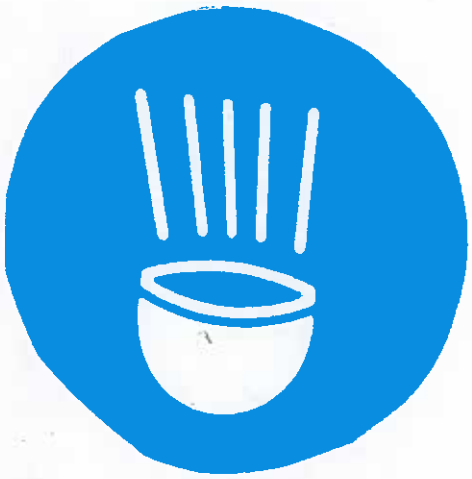

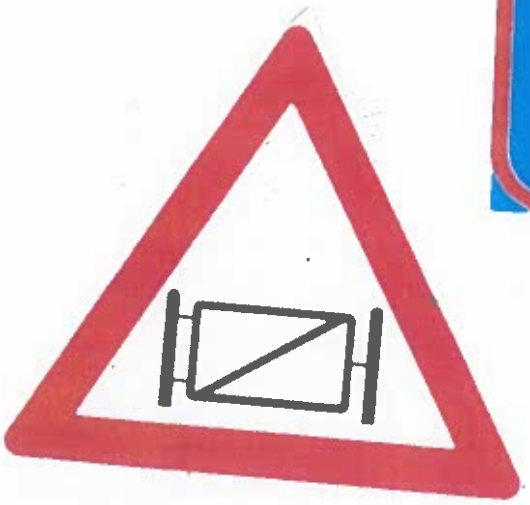

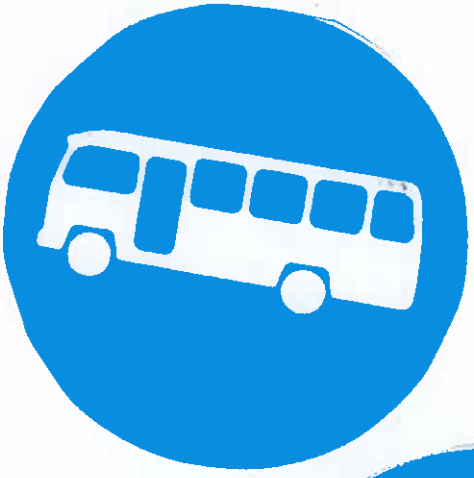

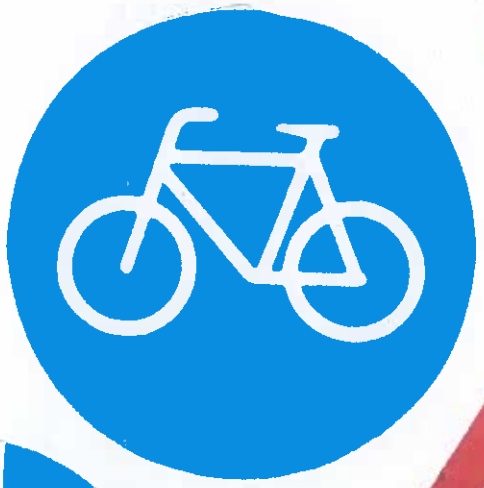

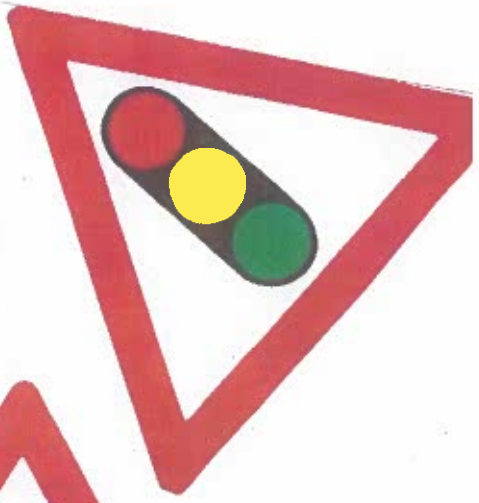

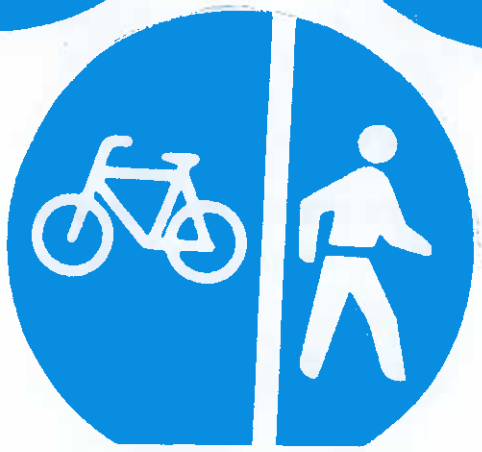

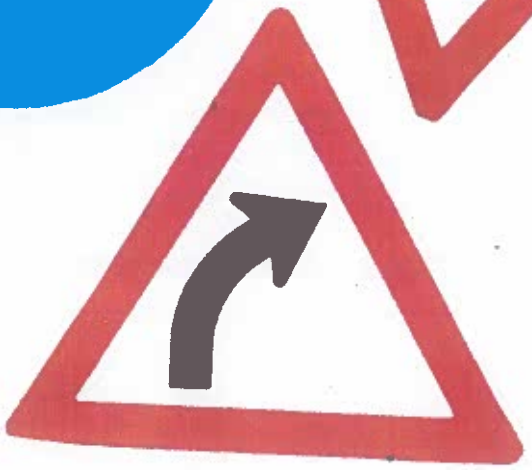

The following questions are additional questions for the Learners Licence Computer test.

1.

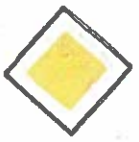

When travelling on a road with this sign, it indicates to the driver that…

a) He/she has the right of way at the intersections ahead.
b) Traffic from the other directions and roads have right of way
c) He/she should yield to traffic from the right.

2.

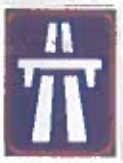

This sign can be found at the beginning of a...

a) Single Freeway
b) Bridge
c) Dual Freeway

3.

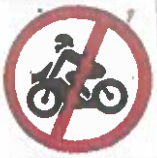

This road sign indicates to the road user that …

a) He/she may not park there because it is a reserved parking.
b) He/she may park there facing any direction.
c) No motor cycles shall proceed beyond this point.

4.

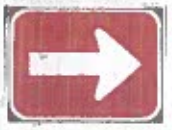

What is the purpose of this sign?

a) Only vehicles with special permission must drive straight on.
b) To idicate that you must proceed straight only.
c) To indicate that there is a one- way carriageway to the left

---

5.

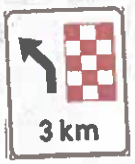

This sign shows you that…

a) There is a picnic spot at the next intersection
b) Heavy vehicles must turn left at the next intersection
c) You may use this area for stopping in case of failed brakes.

6.

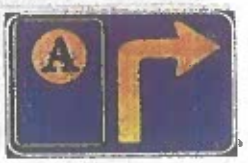

This sign shows the driver of the vehicle that...

a) There is an alternative route at the next intersection to the right.
b) The road turns to the right only
c) At the next intersection the driver must turn right.

7.

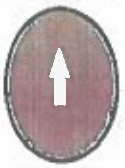

This road marking indicated to drivers that..

a) Drivers should proceed straight only if it is safe to do so
b) They may proceed only in the direction indicated by the arrow
c) They may proceed to the left only if the lane on the left is clear.

8.

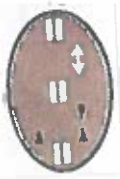

This road marking warns that...

a) no overtaking is allowed
b) the right lane is a one-way
c) the right lane is a reversible lane

9.

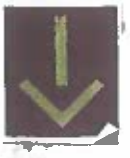

This sign indicates that...

a) the lane is for slow moving traffic only
b) this lane is for fast moving traffic only
c) you may drive there

10.

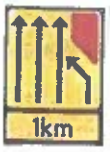

This sign indicates to the driver that there...

a) is an obstruction in the road 1 km ahead that affect the traffic movement
b) are obstructions in the road for 1 km
c) are road works within 1 km

11.

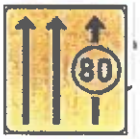

This sign indicates to the driver of the vehicle that...

a) the minimum speed limit in the right hand lane is permanently 80 km per hour
b) the minimum speed limit in the right hand lane is temporarily 80 km per hour
c) the minimum speed limit in the right hand lane is 80 km per hour

---

12.

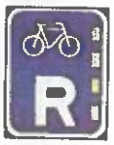

This sign shows to drivers that...

a) They must use that part of the road
b) That part of the road is reserved for pedal cyclists
c) There is parking for cyclists there.

13.

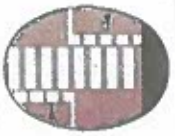

Before this road marking one would usually find the following sign...

a) level crossing ahead
b) A marked pedestrian crossing ahead
c) You must be on the lookout for cyclists

14.

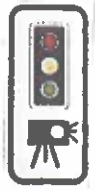

This sign shows you that...

a) The taking of photographs is not permitted
b) There is a camera monitoring the intersection at the traffic light
c) There is a photographic studio

15.

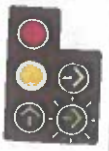

This sign indicates that…

a) The driver must stop first before turning right
b) The driver must turn right at the robot
c) The vehicles who want to turn in the direction of the flashing arrow may do so, but other vehicles must stop.

16.

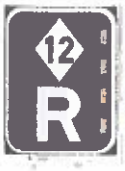

When you see this sign you know that…

a) You may not drive in this lane with a motor car.
b) You may drive in this lane in a car provided there are at least four occupants.
c) You have to travel 12 km to the nearest rest rooms.

17.

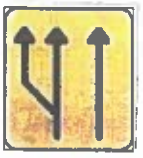

When approaching this sign, the driver knows that…

a) the people driving on the left side of the road must turn left.
b) A lane is added to the left of a two-way roadway
c) Vehicles may be overtaken on the left side from there on.

18.

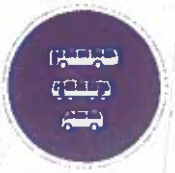

This sign indicates to the driver that…

a) Buses, midi buses and mini buses may not use this road.
b) Any vehicle may use that road when the road is not busy.
c) Buses, midi buses and mini buses have to use that road.

---

19. You may not ….

(i) run the engine of your vehicle unattended.
(ii) use your vehicle without a fuel tank cap.
(iii) spin the wheels of your vehicle when pulling off.

Select the correct combination
a) None of the above are allowed
b) Only (ii) is not allowed
c) Only (i) and (ii) are not allowed

---

20. When is overtaking prohibited?

a) When approaching any place where visibility is poor
b) When driving at night
c) When driving on a multi-lane roadway

21. The lights of your vehicle parked on a public road between sunset and sunrise need not be kept lighted when the vehicle is parked...

(i) 10 m from a lighted street lamp
(ii) next to the roadway of the road
(iii) in a demarcated parking area

Choose the correct combination:

a) only((ii) and (iii) are correct
b) Only (i) and (iii) are correct
c) All of the above are correct

---

22. When must a driver of a heavy motor vehicle use driving signals to warn other road users?

a) Only at night
b) It is not compulsory to give warning signals
c) When he/she intends to stop or turn to the left or right.

---

23. The duty of the driver when re-filling the fuel tank with petrol or inflammable fuel?

a) The driver may not cause or allow the engine to run whilst petrol or other inflammable fuel is being transferred into the fuel tank
b) He/she may start the engine whilst the petrol or other inflammable fuel is being transferred to check if the fuel tank is full.
c) He/she may only allow the engine to run if diesel is being filled

---

24. What type of heavy motor vehicle or combination of motor vehicles are restricted to travel at a maximum speed of 80 Km/h?

a) An articulated motor vehicle of which the gross combination mass of truck- tractors exceeds 9 000 kg.
b) Only vehicles carrying goods which belong to the government and traffic police.
c) Any heavy motor vehicle carrying goods.

---

25. You may ...

a) allow a passenger to give hand signals on behalf of the driver
b) Allow a child to sit on the passenger's lap on the front seat
c) Put your arm out of the window only to give legal hand signals.

---

26. When is it permissible to park in a "no stopping" area?

a) It is not permissible to park where stopping is not permitted
b) Only if no other parking area is available
c) Parking is permissible; however, only stopping is not permissible.

27. When must the parking lamps of a vehicle be switched on when you park it?

a) When visibility is poor
b) After sunset and when more than 12 m ~~for~~ from a lighted street lamp
c) When driving in mist or fog

---

28. Where may you legally stop your vehicle?

a) 5 m from a pedestrian crossing
b) 4 m from a tunnel
c) 6 m from a railway crossing reserve

---

29. When is it permissible to encroach on the right- hand of the roadway with traffic travelling in both directions?

a) Only when visibility is good
b) During the daytime
c) When permitted by a road traffic sign

---

30. Whilst the vehicle is in motion the driver may...

a) Hold a cell phone provided the driver keeps at least one hand on the steering wheel
b) Type an SMS
c) Not hold a cell phone with any other part of the body

---

31. When may a person or animal sit or stand on a roof or running board of a moving vehicle?

a) No person or animal may occupy the roof, running board or any other place on top of a vehicle whilst it is in motion
b) Only animals may be carried on the roof of a vehicle
c) Only when there is no space inside the vehicle.

---

32. A heavy motor vehicle must be equipped with an efficient exhaust silencer which...

a) keeps noise to minimum level
b) Does not emit exhaust gas or smoke from the engine which I so dense that it obstructs the vision of other road users.
c) Emits a colourless gas.

---

33. To enable the driver to monitor the traffic situation he uses the ...

a) Mirrors
b) Speedometer
c) Gear lever

34. Which statement is true?

a) No person shall operate a vehicle on a public road in such a manner as to cause excessive noise.
b) A person may only drive a motor vehicle in such a way that it causes excessive noise in an urban area.
c) A person may only drive a motor vehicle in such a way that it causes excessive noise outside built up area.

---

35. How far may you park from the left edge of the road way outside an urban area?

a) Not more than 450 mm from the edge of the roadway
b) Not more than 1 m from the edge of the roadway
c) A vehicle may not be parked in the roadway unless in a parking area.

---

36. The driver of a vehicle shall not cross a public road unless...

a) he/she looks and signals his/her intentions and then moves onto the roadway.
b) The road is clear of moving traffic for a sufficient distance to allow him/her to cross the road without obstructing any traffic
c) He/she looks into the rear view mirror, engages gears and accelerates, so that he/she can enter the road.

---

37. What type of requirement is compulsory regarding triangles on motor vehicles?

a) every heavy motor vehicle with a GVM exceeding 3500 kg must carry emergency warning signs (triangles)
b) Only vehicles carrying passengers for reward must carry triangles
c) Triangles are not compulsory.

---

38. What should a driver consider when following another vehicle?

a) the driver should follow at a safe distance and be able to stop the vehicle safely in an emergency situation or should the vehicle in front slow down or stop.
b) The driver should be able to see the rear of the tyres of the vehicle in front.
c) The driver should follow another vehicle keeping three car lengths behind.

---

39. Trailers of which the gross vehicle mass does not exceed 10 000kg...

a) Shall be filled with yellow reflective material to the sides of the vehicle only.
b) Shall be fitted with yellow reflective material to the sides and the rear of the vehicle.
c) Are not required to fit reflective material to the vehicle.

---

40. When flags have to be used to indicate projections...

a) They must be red, and at least 300 mm x 300 mm.
b) They may be any colour as long as they are visible.
c) They must be any size red flag.

41. How far behind a vehicle should the warning triangle be placed?

a) At least 100 m
b) At least 45 m.
c) At least 30 m.

42.

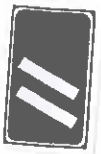

This sign indicates to a driver that a high speed exit is...ahead.

a) 2 km
b) 20 meters
c) 200 meters

43.

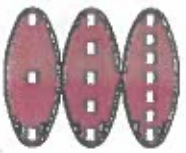

What is the function of the line WM2?

a) It's a dividing line.
b) It warns the driver to slow down.
c) It tells the driver that the road will be splitting.

44.

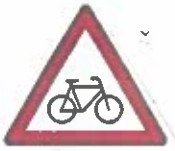

What action must you take when you see this sign?

a) Warn drivers of cyclist ahead for the next 2 km
b) Slow down and be on the lookout for cyclist who may be using or crossing the road for the next 2 Km
c) You must drive behind cyclists for the next 2 Km

45.

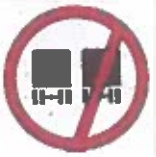

This sign shows the driver that ...

a) A goods vehicle may not overtake any other vehicle.
b) Motor vehicles may not overtake goods vehicles.
c) There may not be any overtaking by goods vehicles.

46.

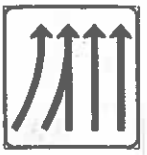

This sign indicated to the driver of the vehicle that ...

a) There are heavy vehicles entering the road from the left.
b) She/he is entering a highway.
c) Two additional lanes are added to the road, without a reduction in the total number of lanes.

---

47. A temporary sign...

a) Is of less consequence to road users than a permanent sign.
b) Need not be taken seriously at all times of the day.
c) Has the same legal significance as a permanent sign.

48.

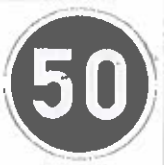

What is the purpose of this sign?

a) To regulate the speed of heavy vehicles
b) To show the maximum speed Vehicles can travel.
c) To regulate the minimum speed of traffic

49. What is the purpose of an accelerator?

a) It is used to turn a vehicle in an emergency
b) It is used to stop a vehicle
c) It is used to increase or decrease the speed of a vehicle

50.

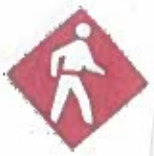

This sign indicates that...

a) only pedestrians are allowed in this area
b) children may be crossing
c) pedestrians have priority and only delivery and emergency vehicles allowed

---

51.

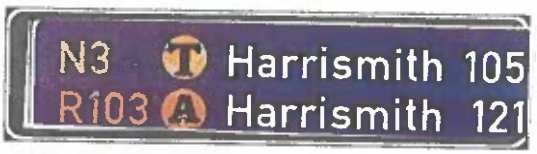

This sign indicates...

a) How much toll you will have to pay
b) a toll road and an alternative for a toll road
c) which way all vehicles must go

52.

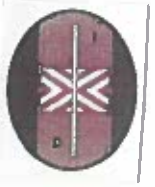

This road marking warns the driver that ...

a) there is a pedestrian crossing in the road.
b) there is a speed hump in the road
c) he/she must lookout for a level crossing

53.

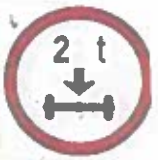

This road marking shows you that...

a) a lane reserved for buses only
b) traffic may not pass it on either side
c) you can pass slow moving trucks

54.

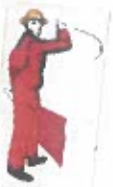

The flag signal that is being shown, is instructing the driver to...

a) Proceed
b) Stop
c) Drive slowly

55.

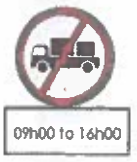

This road sign shows that...

a) Delivery vehicles may not park there from 09h00 to16h00
b) All delivery vehicles may park there in those times
c) Heavy goods vehicles may not drive there between those times.

56. What should the driver do before opening the door after having parked in a marked parking space next to the roadway?

a) Check the appropriate blind spot.
b) Apply the parking brake.
c) Allow the passengers to get out first.

---

57. Which statement is true?

a) A heavy vehicle may be used on a public road with an ineffective fuel cap, as long as the driver will not be travelling fast.
b) A heavy vehicle may be used on a public road with an ineffective fuel cap if the tank is not full and the opening is closed with a rag.
c) A heavy vehicle may not be used on a public road if the fuel tank is not fitted with a fuel cap.

---

58. What type of brakes must be fitted on a heavy motor vehicle?

a) Service Brakes
b) Service brakes, parking brakes and emergency brakes
c) Parking brakes

---

59. What is the purpose of rear view mirrors?

a) To allow the driver to monitor the traffic situation in the rear.
b) To help shave or put make up.
c) To assist the driver.

---

60. What is the maximum blood alcohol level for a Professional driver?

a) 0.02 grams of alcohol per 100ml of blood
b) 0.05 grams of alcohol per 100ml of blood
c) 0.08 grams of alcohol per 100ml of blood

---

61. What is the maximum permissible blood alcohol concentrate?

a) 5.00 grams of alcohol per 100ml of blood
b) 0.05 grams of alcohol per 100ml of blood
c) 0.50 grams of alcohol per 100ml of blood

---

62. A vehicle is considered abandoned by the driver...

a) the vehicle has been left on any road for more than 7 days
b) such a vehicle is left on a public road for 24 hours
c) Vehicle left in the same place for more than one month

63. When is it permissible to drive with the engine uncovered?

a) The engine may be uncovered during the daytime.
b) The engine may be uncovered providing that it is not noisy.
c) The engine must be so covered that it is not a source of danger.

---

64. What is the function of the clutch?

a) It is used to disconnect the engine from the transmission
b) It is used to reduce the speed of a vehicle
c) It is used to freewheel down a hill

---

65. Which statement is correct?

a) A heavy motor vehicle may be fitted with a spot lamp to add an extra beam for when it rains
b) A heavy motor vehicle may not be used on a public road if it is fitted with a spot lamp that can emit a beam of light that can be deflected in any direction
c) A heavy motor vehicle may be fitted with a spot lamp to warn others of road works.

66.

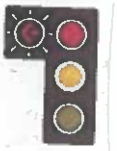

This signal has the same significance as a...

a) Cul-de-sec sign
b) Yield sign
c) Stop sign

67.

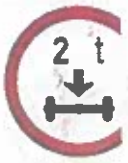

This sign indicates the limit of?

a) The minimum mass load of all axles
b) The maximum mass load of all axles
c) An axle's mass load

68.

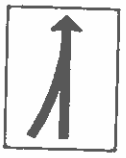

This sign shows the road user that...

a) There is an exit to the right.
b) The road is splitting.
c) The two lanes are merging.

69.

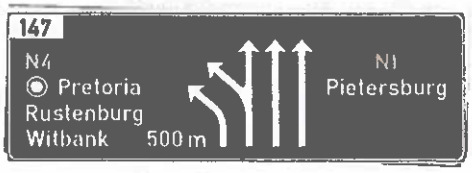

Where do you find this sign?

a) On any public road indicating single exit lanes
b) On a freeway indicating dedicated exit lanes
c) Only in town or suburbs

70.

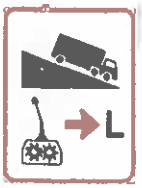

This sign advises drivers of heavy vehicles...

a) That they should be travelling at the lowest gear
b) That learner drivers should not drive there as it is too dangerous
c) To engage the lower gear to keep to a lower constant speed and prevent brake overheating.

71.

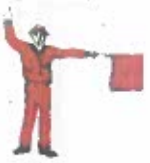

The flag signal being show, is instructing the driver to...

a) Proceed
b) Stop and pass on the right side when it is safe to do so
c) Be careful of construction vehicles

72.

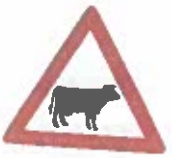

This sign warns road users...

a) of possible presence of cattle on the road
b) that ox carts may be found on that part of the road
c) that cows may cross the road at night

73.

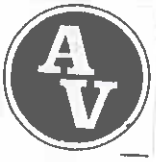

What does this sign stand for?

a) Abnormal Vehicles only
b) Ambulance only
c) Agricultural Vehicles only

74.

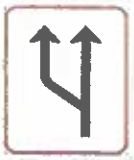

This sign indicates to the driver that...

a) One lane is splitting into a dual lane
b) Lanes are meeting
c) There is a one- way traffic ahead

---

75. What is the duty of a driver regarding pedestrians crossing within a pedestrian crossing?

a) A driver must yield right of way to a pedestrian crossing.
b) A driver must yield to all pedestrians wishing to cross or enter a public road.
c) A driver must only stop for a pedestrian wishing to enter the roadway at a pedestrian crossing.

---

76. What must you use to shift from one gear to another?

a) Parking brake and clutch
b) Foot brake and gear lever
c) Gear lever and clutch

77. What are the requirements for exhaust silencers?

a) Exhaust silencers must be professionally checked once a year.
b) Driver must ensure that no gas or smoke leaks into the cab or passenger compartment o the vehicle.
c) The exhaust silencer must not allow the gas or smoke to be emitted to the right rear of the vehicle.

---

78. What is the purpose of the gear lever?

a) To select the appropriate gear
b) To drive down a steep decent
c) To assist with braking

---

79. No person shall...

a) Be on foot while waiting for a taxi.
b) Be on foot on a freeway under normal circumstances
c) Be on foot while hitch hiking

---

80. What is the function of a parking brake (handbrake)?

a) To assist parking a motor vehicle with faulty brakes.
b) To assist in negotiating a U-turn.
c) To keep a parked vehicle stationery.

---

81. When is it required to give driving signals?

a) When the driver intends to stop or turn to the left or right a visible signal must be given.
b) Only when turning right.
c) Signals are only necessary at night.

---

82. When driving a motor vehicle, what is the minimum safe following distance to maintain when following another vehicle?

a) a distance determined by means of the two second rule.
b) A driver may drive as close as possible so that over-taking is easier.
c) Five meters at 100 Km/h

---

83. Any person under the influence of intoxicating liquor or a drug...

a) may occupy the driver seat of a motor vehicle of which the engine is running as long as the vehicle is stationery.
b) May sleep in the driver seat of a motor vehicle while the engine is running.
c) May not occupy the driver seat of a motor vehicle of which the engine is running.

84.

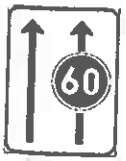

When a vehicle is travelling in the right hand lane, as shown in this sign, the driver must...

a) drive slower than 60 Km/h.
b) Drive faster than or drive 60 Km/h.
c) Overtake vehicles in the right lane that are travelling slower than 60 km/h.

85.

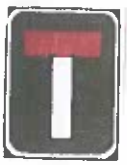

This type of sign is known as...

a) A regulatory sign.
b) A warning sign.
c) An information sign.

---

86. When may a motorcycle pass another motorcycle in the same lane?

a) at all times.
b) Only in an urban area.
c) Never

---

87. The use of temporary sign implies that for some reason...

a) The rules of the road do not apply.
b) Circumstances on the roadway are not normal.
c) Traffic has to move slowly

88.

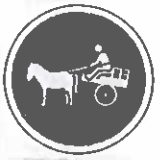

When you see this sign, it means that ... must use that portion.

a) all two wheeled vehicles
b) only animal drawn vehicles
c) only horse drawn vehicles

89.

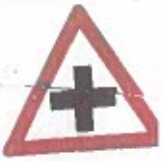

Where can this sign be seen?

a) At Hospitals
b) Near a one-way
c) On any road

---

90. You violate the traffic law if you ride your motor cycle or motor tricycle...

a) with a code 1 learners licence
b) carrying a passenger while you have only a code 1 learners licence.
c) with a code 1 learners licence and you are 18 years old.

91. A heavy motor vehicle must be equipped with an efficient silencer which...

a) must be so maintained that it does not cause a vibration in the cab
b) does not have to be maintained as long as it does not make noise
c) must be so maintained that the smoke or gas does not leak into the cab or passenger compartment of the vehicle

---

92.

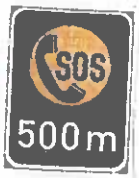

When seeing this sign the driver is informed that...

a) there are no cell phone reception for 500 meters
b) there is an emergency phone 500 meters ahead in the road
c) there is a public pay phone ahead

93.

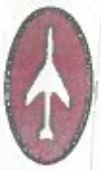

This road marking indicates...

a) Planes having problems may land here
b) That drivers must beware of low flying aircraft
c) That the lane will take you to the airport

94.

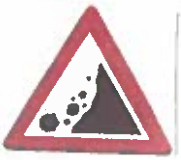

This sign warns against...

a) the possibility of falling rocks
b) road works
c) a steep decline

95.

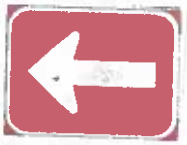

This sign is found on public roads where the direction of traffic is...

a) restricted to the left only
b) restricted to one way only
c) restricted to two way traffic only

96.

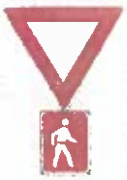

Where will you find this sign?

a) at intersections and pedestrian crossings
b) Near schools
c) on a freeway

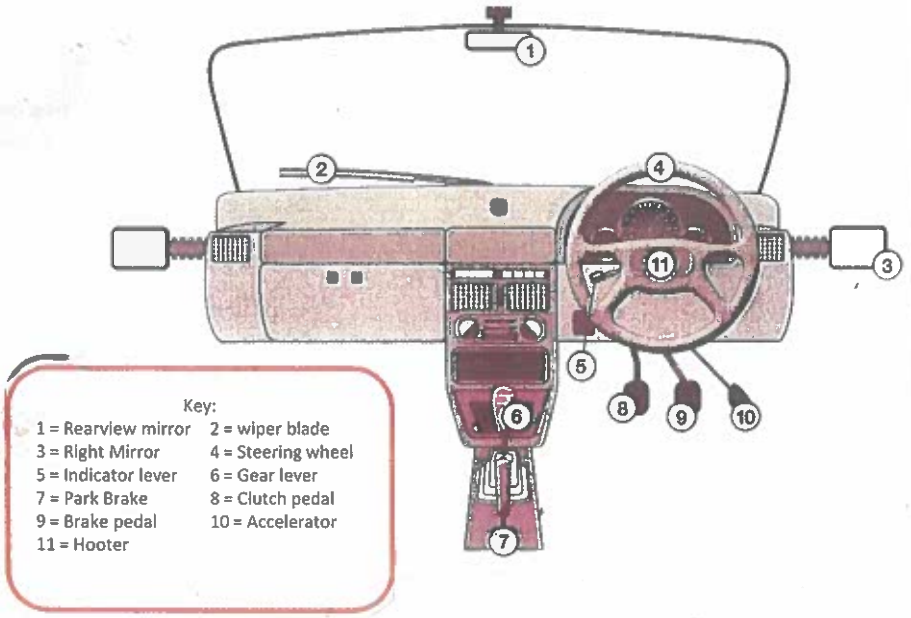

Study the diagram below and answer the following questions.

97. Control no. 4 is the...

a) Parking brake
b) Direction indicators
c) Steering wheel

---

98. Which control on the sketch, is used to disconnect the engine from the transmissior

a) 8
b) 9
c) 10

---

99. When intending to change direction the following controls must be used...

a) 1+3+5
b) 1+8+9
c) 3+6+10

---

100. Which control is used when it is raining?

a) 8
b) 5
c) 2

---

101. When control number 9 is used, the distance it takes the driver of a motor vehicle to stop is.....

(i). longer on a wet road than on a dry a road

(ii) longer if the vehicle is travelling at a higher speed

(iii) longer if the vehicle is loaded

SELECT THE COORRECT COMBINATION

A. All of the above are correct

B. None of the above are correct

C. Only (i) is correct

102.

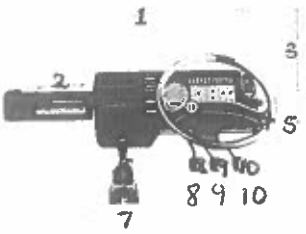

The following control is used to change the direction of the vehicle.

A. 6

B. 4

C. 5

103.

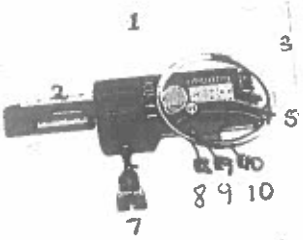

The .....warns other road users of your intention to steer to the right or left, or turn to the right or left.

A. 5

B. 7

C. 11

104.

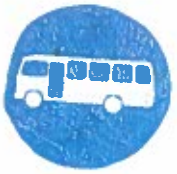

This road sign commands that only.....may use this part of the road.

A. Midi buses

B. Abnormal vehicles

C. Delivery vehicles

105.

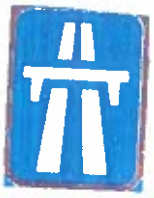

What is the purpose of this road sign?

A. To indicate that a freeway begins at the sign and that the rules that apply to freeways are effective from here.

B. To indicate that a single- carriage freeway

C. Bridge

106.

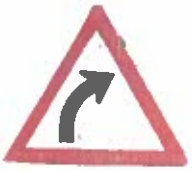

This road sign informs you of what?

A. U-shaped curve ahead to the right

B. A gently curve ahead to the right

C. A sharp curve ahead to the right

107.

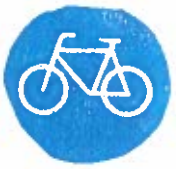

What does this road sign command?

A. Cyclists may not use this part of the road indicated by this sign

B. Two wheeled vehicles may use this part of the road.

C. Cyclists may use only the part of the road indicated by this sign.

108.

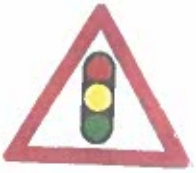

This road sign warns you of a .....

A. Primary school ahead

B. Traffic signals ahead

C. Pedestrian crossing ahead

109.

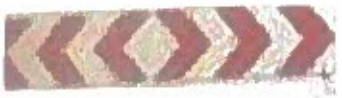

The appropriate reaction to this sign is to.....

A. stop, as the road is closed

B. turn around as the road ends

C. slow down and prepare to stop if necessary

110.

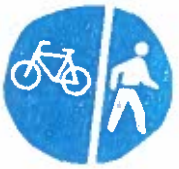

This road sign commands that this part of the road may be used by.....

A. Cyclists and pedestrians only

B. Bikers only

C. Elderly people on bicycles only

111. When moving off from a stationary position at the side of the road, what is the responsibility of the driver?

A. The driver must ensure that it is safe and he/she will not interface with traffic approaching from any direction.

B. The driver must join other traffic as quickly as possible

C. The driver must indicate his/her intention and then move off

112.

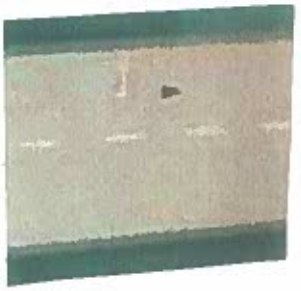

The road marking tells you that.....

A. you may never park next to the road indicated by black arrow

B. you may not stop next to the road over there

C. the road is under construction

113. When is it permissible to park in a "no stopping "area?

A. Parking is permissible, however, only stopping is not permissible

B. Only if no other parking area is available

C. It is not permissible to park where stopping is not permitted

114.

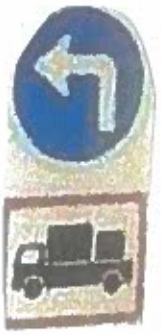

When the driver sees this sign, he/she must.....

A. turn left at the next road if he/she drives a delivery vehicle

B. turn left if he/she drives a goods vehicle

C. turn left at the stop sign

115. You may not.....

(i) run the engine of your vehicle unattended

(ii) use your vehicle without a cap on the fuel tank

(iii) spin the wheels of your vehicle when pulling off

SELECT THE CORRECT COMBINATION

A. Only (i) and (ii) are correct

B. Only (ii) is not allowed

C. None of the above are allowed

116.

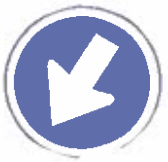

When seeing this sign the driver knows that he/she must.....

A. proceed on the left side of the road

B. keep in the left lane only

C. pass to the left of the obstacle on which the sign has been placed

117. Which of the following statements is correct? A silencer.....

A. need not be fitted

B. with a small hole is acceptable

C. must be fitted to a vehicle to restrict engine noise to acceptable levels

118.

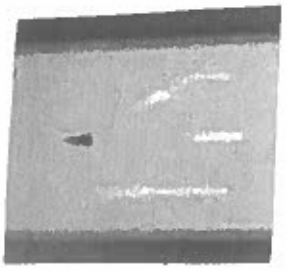

What will this road marking indicate to the driver?

A. No overtaking is permitted

B. Lanes are reducing from the right

C. The vehicle in the right hand lane has right of way

119. Which one of the following statements is correct?

A. Pedal cycles are not permitted on a freeway

B. Racing cycles may be ridden on a freeway during the day only

C. Pedal cycles may not be ridden on the shoulder of the freeway

120.

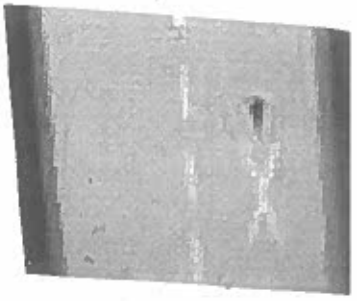

This road marking warns you that.....

A. you will have to change lanes ahead

B. a railway line will be crossing the road at the same level

C. *you may not enter this parking area*

121. When you only have a learners licence for a heavy motor vehicle.....

(i) then there must be someone with you in the vehicle with the same driving licence

(ii) you are not allowed to drive on a freeway

(iii) no passengers are allowed with you in the vehicle

SELECT THE CORRECT COMBINATION

A. all of the above are correct

B. Only (i) is correct

C. Only (i) and 9iii) are correct

122.

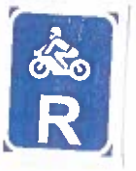

This sign shows to riders of motor cycles that.....

A. they have preference in that part of the road

B. they must use that part of the road

C. there is a parking for motor cycles there

123.

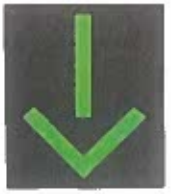

This sign indicates that.....

A. this lane is for fast moving traffic only

B. you may drive there

C. this lane is for slow moving traffic only

124.

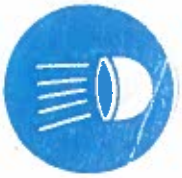

What should be your reaction when you approach this road sign?

A. Switch headlights on

B. Turn up the volume of your stereo

c. Drive at high speed

125.

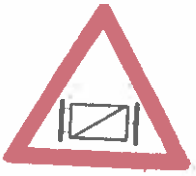

Where can you discover this road sign?

A. At any road

B. At a railway crossing or roadway ahead

C. On rural roads

126. On which side of roadway may you drive if the roadway is wide enough without endangering other traffic?

A. A driver shall drive on the left hand side of the roadway

B. A driver may encroach or drive on the right –hand side of the roadway if the car infront is driving slowly

C. A driver may driver on the right-hand side provided there is no traffic

127.

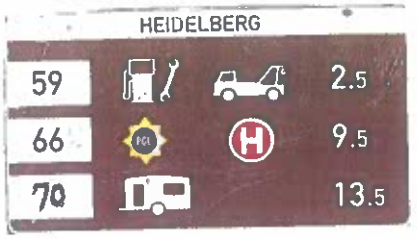

This sign indicates.....

A. Information to road traveler

B. Sequence of services and facilities

C. Break down and car pick up 59km away