PUNJAB COLLEGES
RAWALAKOT

Group-I

Asiya Ijaz

**CT #** 03
**Syllabus:** Chapter # 02
**Total marks:** 20
**Board:** Federal Board F-2
**Subject:** Biology

**Class:** Part-II
**Time allowed:** 40 min
**Date:** -08-2022
**Name:** _____
**HOD Sign:**_____

**Q1. Choose the correct option A/B/C/D by filling the relevant bubble for each question.**

**i. Bone Forming cells are**

a. Osteoblast ○ b. Osteoclast ○
c. Osteocyte ○ d. chondrocytes ○

**ii. In skull the joint is found at suture**

a. Fibrous ○ b. Cartilaginous ○
c. Synovial ○ d. Both A and B ○

**iii. The first cervical vertebrae**

a. Atlas ○ b. Axis ○
c. coccygeal ○ d. Sacrum ○

**iv. Fibrocartilage is found in**

a. Intervertebral discs ○ b. cartilage of knee ○
c. Epiglottis ○ d. Both A and B ○

**SHORT QUESTIONS**

**Q.2: Attempt all given short questions. 3*2 = 6**

i. What is difference between rheumatoid arthritis and Gouty arthritis?
ii. Write down difference between bone and cartilage?
iii. Where metaphysis is present? What is epiphyseal line?

**LONG QUESTIN**

**Q3. Attempt all long questions**

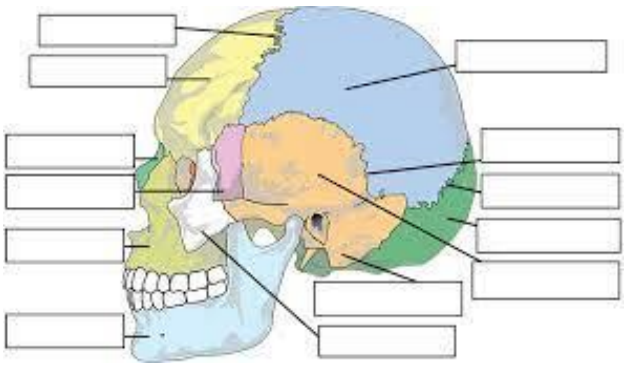

**a**. label the bones of diagram showing below? 3.5

Write down name the joints shown below? 3.5

Group-I

Asiya Ijaz

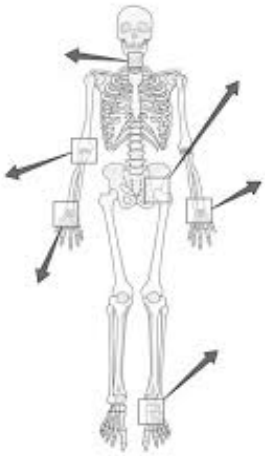

C. label the diagram of the joint shown below and write its name. 3

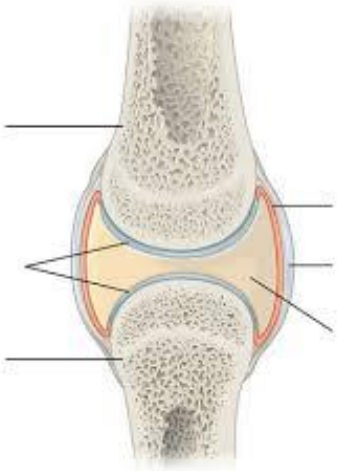

GOOD LUCK ☺