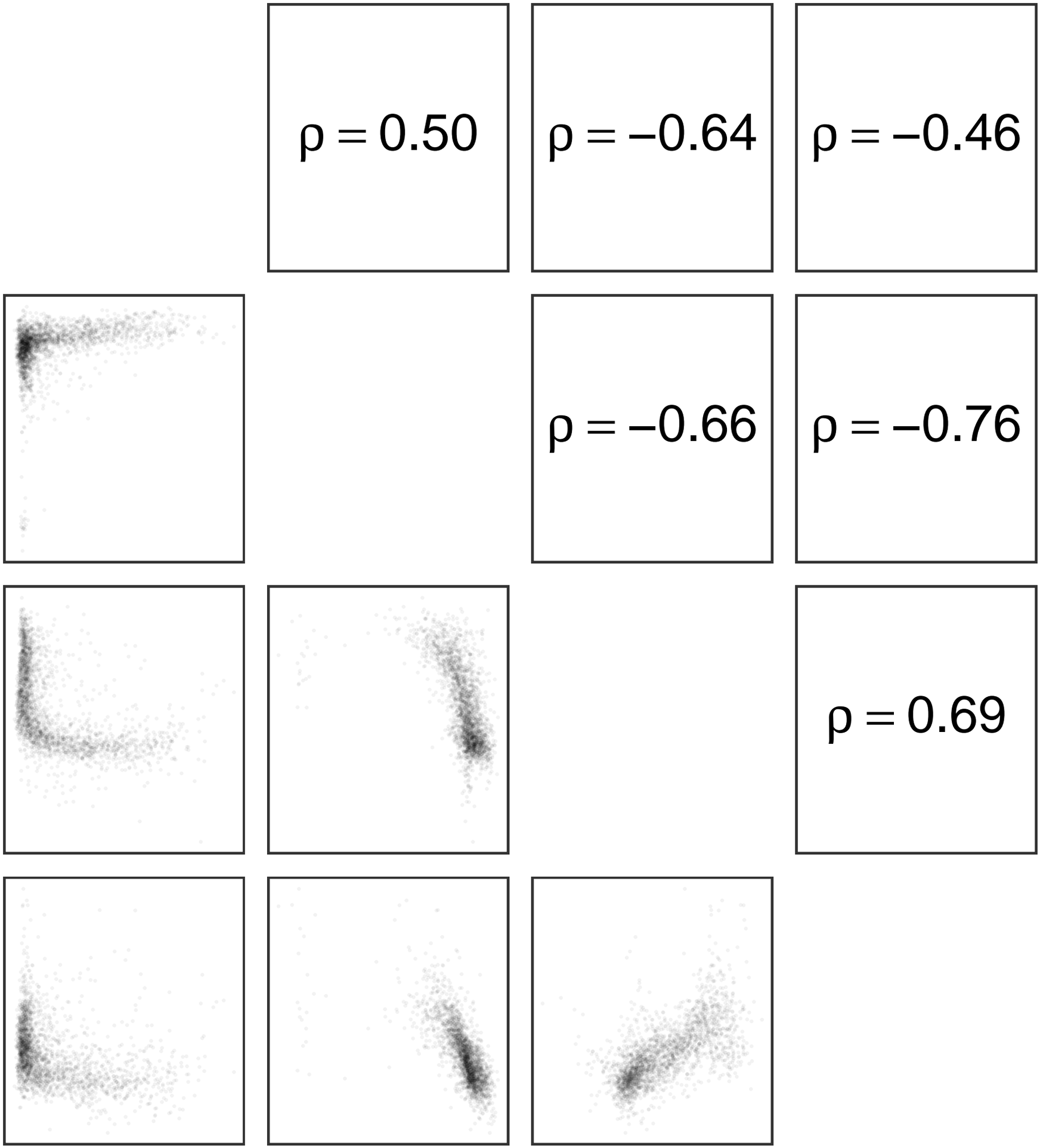
ρ = 0.50
ρ = –0.64
ρ = –0.46
ρ = –0.66
ρ = –0.76
ρ = 0.69