OFFER! OFFER! GET 5 COMPLETE SETS OF EXAMS FOR EACH CLASS @ 100 SHILLINGS ONLY

NB: EACH SET HAS ALL SUBJECTS AND MARKING SCHEMES CALL 0743505350

GRADE FOUR EXAMS

FOR ANSWERS AND MORE SETS OF EXAMS, SMS OR WHATSAPP: 0743505350

END OF TERM 1 2020

Grade 4

Agriculture

a)Name 3 types of soil (6marks)

_____

_____

_____

b)Name four materials that can be used to make a compost manure (8marks)

_____

_____

_____

_____

c)**Match the type of soil with its use** (6marks)

Loam	construction
Clay	cultavation
Sand	modelling

d) Name two physical characteristics of soil (4marks)

_____

_____

e) Name 3 uses of water in the farm (6marks)

_____

_____

_____

f) Name three places where water can be stored for future use (6marks)

_____

_____

_____

g) **Identify the words and re-write them correctly** (6 marks)

remanu - _____

iosl - _____

lapnts - _____

h) **Read and answer the questions below** (8marks)

The smoothness or roughness of soil is called _____

Clay soil feels _____

Sand soil feels _____

The best soil for planting rice is _____

END OF TERM 1 2020

ART & CRAFT AND MUSIC

GRADE 4

<u>ART AND CRAFT</u>

a)**Name the colors of the following things** (10 marks)

Grass _____

Sky _____

Soil _____

Milk _____

Hair _____

b)Name three tools that you can use to draw (6marks)

_____

_____

_____

c)Drawing an arrangement of non living things is called still life drawing. Give 4 examples of still life objects (8 marks)

_____

_____

_____

_____

d)Draw a human face from memory and smudge it neatly (6marks)

MUSIC

a)Name the first three colors of the national flag starting from the top (3marks)

_____

_____

_____

b) Write down stanza 3 of the national anthem in English (4marks)

_____

_____

_____

_____

_____

_____

c) **Match the following musical instruments with their method of playing** (5marks)

Guitar	blowing
Drum	shaking
Kayamba	plucking
Whistle	hitting

d) Name the following pictures (8marks)

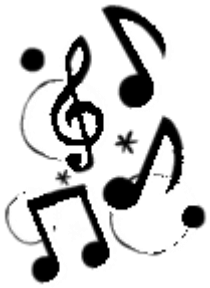

_____

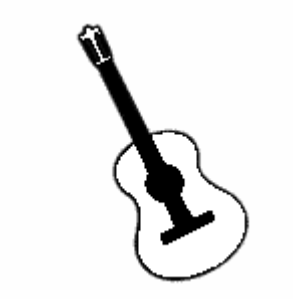

_____

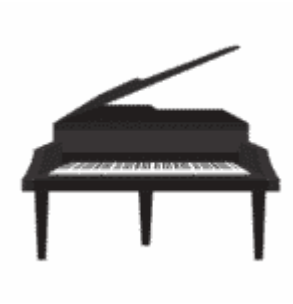

_____

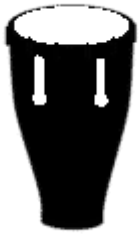

_____

END OF TERM 1 2020

CRE

GRADE 4

1.Name the first three books found in the old testament (3marks)

_____

_____

_____

2. The story of creation is found in the book of _____(2mks)

3. The father in law of Moses was called _____(1mk)

4. Name **three** animals found in water created by God (3mks)

_____

_____

_____

5. King _____ built a temple in Jerusalem for worship. (2mks)

6. Jesus was tempted _____times. (1mk)

7. Lazarus stayed in the tomb for _____ days.(1mk)

8. Draw a church and neatly color it. (4 marks)

9. Which month do we celebrate the birth of Jesus _____(2mks)

10. Mary always say the truth.She is _____(2mks)

11. Jesus turned how many jars of water into wine _____ (2mks)

12. Name 3 books found in the New Testament (3mks)

_____

_____

_____

13._____ was the spokesman of Moses. (1mk)

14. The king that had the children of Israelites as slaves was called _____(2mks)

15. State three ways in which we help our parents at home (3mks)

_____

_____

_____

16. Name the two divisions of the bible (4mks)

_____

_____

17. The priest who stayed with Samuel in the temple was called_____(1mk)

18. The father of Jesus worked as a _____ (1mks)

19. Name three fruits of the Holy spirit (6mks)

_____

_____

_____

20. Jesus healed the man with a withered hand on a _____ day. (1mks)

21. Jesus was crucified on the _____ (1mk)

22. Name two members of a nuclear family (4mks)

_____

_____

END OF TERM 1 2020

ENGLISH ACTIVITIES

Grade 4

Task 1

Read the friendly letter below and fill the blank spaces with the following words (8marks)

Thank you invitation hope celebrate birthday dear accept happy

Albert Peter,

P.O Box 3,

Kwale.

4th March 2020.

_____ John,

I _____ you are doing well. Receive warm greetings from my family members. I want to

_____ very much for your kind _____ to your _____ party which i received yesterday.

I want to promise you that i will not miss to come and _____ your tenth birthday.

I am glad that you have invited my sister and my cousin Mark. They are also very _____ but

they are insisting to come with our cat Kitty. Please tell me if you _____ their request so that we

can come with her.

I am much sure we will enjoy the party.

Your sincere friend,

Albert.

Task 2

a) Write the plurals of the following sentences (5marks)

1. My name is very short.

_____

2. She went to the shop to buy a shelf.

_____

3. The chief received a letter.

_____

4. The book is hers.

_____

5. This baby is good.

_____

b) Fill the gaps correctly (3 marks)

Small	Smaller	_____
Cold	_____	Coldest
_____	Better	Best

c) **Arrange in alphabetical order (2 marks)**

Lorry, Lip, Late, Lamp, Ladder

_____

Cry, Car, Camp, Carton

_____

d) Arrange correctly (4 marks)

1. old is how Mary ?

_____

2. to school I walk every day

_____

3. cooking is my mother

_____

4. tdopa _____

e) Write the opposite of the underlined words (6marks)

1. Ruth is a polite girl. _____

2. It is good to arrive late at school. _____

3. She was cut by a blunt object. _____

f) **Use the correct pronouns to fill the gaps (6marks)**

1. The pencil belongs to Martha.It is _____

2. These books belong to Paul . They are _____

3. These oranges belong to us.They are _____

g) Fill the gaps(3mks)

1. A person who cuts our hair is called a _____

2. A place where we buy and sell items is called a _____

3. As brave as a _____

Task 3

Make correct sentences using the following words (10 marks)

Visitors

_____

Widow

_____

Sister

_____

Family

_____

Home

_____

Task 4 (8marks)

Read the passage and answer the questions

Tools are **expensive** so we must use them well and take good care of them. Tools can cause accidents if safety rules are not followed. Tools should be maintained properly so that they last longer. Some ways of taking care of them include sharpening tools like pangas, jembes, and knives for easy use. Some tools require proper usage for what they are made for.

Those that are made of sharp edges require a file. A file is used for sharpening blunt edges. Some tools become worn out due to frequent movement of their parts. Others due to contact with water they rust. To prevent rusting paint is applied.

Questions

1. To sharpen a panga one need a _____

2. If safety rules are not followed tools can cause _____

3. The opposite of the word **expensive** is _____

4. What causes rusting of tools? _____

5. Why do we maintain tools? _____

6. Name two tools that need to be sharpened.

   _____

   _____

7. Why do we apply paint on tools? _____

END OF TERM 1 2020

Homescience

Grade 4.

a)**Read and answer the following questions** (2marks)

Rules of cleanliness is called _____

Food that is unhealthy, has alot of sugar and oil is called _____

b) Name three tools for cleaning at home that can be improvised (3marks)

_____

_____

_____

c) Play is a need for the children.Name four play items (4 marks)

_____

_____

_____

d) Name two reasons why we put on shoes (4marks)

_____

_____

e) Name two materials used to make shoes? (4 marks)

_____

_____

f) Write the fuels used by the following cooking items? (4marks)

Jiko _____

Traditional fireplace _____

g) Name the taste of these foods (4marks)

Orange _____

Lemon _____

Banana _____

Watermelon _____

h) Match the healthy habits with what they do to our bodies (4marks)

Wearing clean shoes	helps us not to be thirsty
Doing exercices	prevents us from getting ill
Washing hands before eating	makes our bodies strong
Drinking clean water	protects our feet from getting hurt

i)Name two games you play at school (2marks)

_____

_____

j) Name three foods that can protect our bodies against diseases (3marks)

_____

_____

_____

k) Uncooked food is called _____ 1mark

l) Match the parasites with the place they are found 3marks

Jiggers	hair
Bed bugs	toes and fingers
Lice	dirty bed

m) Write 2 causes of bed wetting 2marks

_____

_____

n) Name two foods that can be stored in a granary 2marks

_____

_____

o) Match the food with where they are packed 3marks

Milk	bottle
Soda	sack
Maize	packet

p) **Read and answer the questions 2marks**

John does not like combing his hair.He does not wash his hair.What parasites are likely to be found in his hair _____

Passing urine while sleeping at night is called _____

q) Name three items that you can use to clean your shoes at home (3marks)

_____

_____

_____

END OF TERM 1 2020

KISWAHILI ACTIVITIES

GRADE 4

Shughuli ya kwanza

1.Jaza nafasi kwa jibu sahihi (Alama 5)

Kila __1___ anafaa kufanya usafi wa __2__. Kila asubuhi,ni __3___ kupiga ___4__ meno ili kuzuia harufu mbaya. Kucha pia zinafaa ___5__ ili zibaki safi kila wakati.

(Vizuri mwili zikatwe mtu mswaki deki)

2. Andika wingi wa sentensi hizi (Alama 10)

Mtoto ameenda kucheza.

_____

Mwalimu amemwita msichana.

_____

Mwizi aliiba kitabu.

_____

Mkulima amenunua kitunguu.

_____

Mpira umepasuka.

_____

3. Kamilisha sentensi(alama 6)

_____ huendesha gari.

_____ huwatibu wagonjwa.

_____ huendesha ndege.

4. Kamilisha methali hizi(alama 3)

Kidole kimoja hakivunji _____

Maji yakimwagika _____

Mavi ya kale _____

5. Kanusha (Alama 10)

Tunasoma vitabu vipya.

_____

Mama amekuja .

_____

Njoo hapa.

_____

Mtoto analia wembe.

_____

Waimbaji wanaimba .

_____

6. Tumia kimilikishi – ake ipasavyo (Alama 10)

Kiatu _____ kimeraruka.

Mwalimu _____ ameenda darasani.

Mtoto analilia kalamu _____

Gari _____ limeanguka.

Nyumba _____ imebomoka.

7. Soma kifungu kisha ujibu maswali(alama 6)

Hamisi alikuwa mkulima hodari. Alikuwa na shamba kubwa ambalo alipanda nafaka kama vile mahindi, mawele na mtama. Ndege ndio walikuwa tatizo kubwa kwake.Walikuwa wakija shambani kula mazao yake. Jambo hili lilimfanya akasirike na kutafuta njia ya kuwawinga wale ndege na watoto wao wanaojulikana kama kinda.

Sehemu nyingine ya shamba lake utawapata wafanyi kazi wakipalilia magugu yaliyoota. Magugu ni mabaya kwani hupigania rotuba na mimea mingine. Pia husambaza magonjwa kwa mimea iliyo na afya. Aidha mkulima hutumia jembe ama panga kupalilia.

Hamisi alikuwa nani? _____

Tendo la kuondoa magugu shambani ni_____

Taja nafaka mbili alizozipanda Hamisi

_____

_____

Mtoto wa ndege huitwa _____

Taja madhara moja ya magugu kuwa shambani _____

END OF TERM 1 2020

MATHEMATICS ACTIVITIES

Grade 4

1.Write in words (4marks)

4009

_____

7865

_____

2. Write in figures (4marks)

Five thousand and five

_____

Thirty thousand five hundred and fifty eight

_____

3. What is the place value of digit 8 in the following numbers (4 marks)

87365

_____

9**8**274

_____

4. Add (4 marks)

a) 5 6 7 8 + 9 =

b) 8 8 8 8 + 7 5 6 6 =

5. What is the sum of nine thousand three hundred and fifty seven and two hundred and ninety four (2 marks)

6. Maina bought three thousand and fifty sacks of maize. He bought eighty seven more sacks. How many sacks of maize did he have? (2mks)

7. What is the total value of each digit in this number 48639 (10 marks)

4 = _____

8 = _____

6 = _____

3 = _____

9 = _____

8. Write the following roman numbers in hindu arabic numerals (4 marks)

V _____

X _____

9. Mary had an orange.She shared it equally to her five children. What fraction did each child eat? (2mks)

10. Circle the odd numbers only (2mks)

24, 36, 19, 10, 97, 120, 2, 44, 84

11. What are the multiples of 9 between 50 and 70? (2mks)

_____

12. Arrange the following numbers in ascending order (2 mks)

546, 768 ,234, 765, 134, 786, 645

_____

13. Paul bought 5 books each at 25 shillings. How much did he pay for all the books? (2mks)

14. Multiply (6mks)

3 4 3

× 2 6

_____

15. 2 0 5

× 1 1 5

_____

16. Mr. Omondi bought 54 books and shared them equally among 12 pupils. How many books was he left with? {2mks}

17. Round off 457 to the nearest tens _____ (2mks)

18. Work out (2mks)

$\frac{11}{12} - \frac{6}{12} =$

19. Which of these fractions is the biggest? (2mks)

$\frac{1}{2}, \frac{1}{4}, \frac{1}{8}, \frac{1}{7}$

_____

20. Four English books costs sh.200. What is the cost of one book?_____ (2mks)

21. What is ¼ of 20?_____ (2mks)

22. Which number comes before ten thousand? _____ (2mks)

23. Which one is not a multiple of 6 (2 mks)

12, 42, 18, 98 _____

24. Draw a cone 2 mks)

25. Work out (2mks)

20 × _____ = 80

26. Karen had 500 chicken. He sold 192 of them. How many chicken remained?

_____ (2mks)

27. Which one of the following is heavier? (2mks)

1kg wool 1kg sand

1kg stones 1kg feathers

_____

28. Which is the next number in the pattern(2mks)

4, 8, 12, _____, 20

29.

	M	CM
	17	4 3
+	8	7 5

_____

_____

30. Numbers whose last digit is 0, 2, 4, 6, 8 are called _____(2mks)

31. 33 × 4 = _____ (2mks)

32. Add using the place value chart (2mks)

8243 + 545 + 5656 =

33. How many days are there in the month of April ? _____ (2mks)

34. 100 shillings note was changed into 20 shillings coins. How many 20 shillings coins were gotten?_____(2mks)

35. Take away 56 from 100 = (2mks)

36. Write **greater than** or **lesser than (2mks)**

486 is _____468

98 is _____89

37. What is the total value of digit 5 in 25641? (2mks)

_____

38. Give two examples of odd numbers =

_____(2mks)

39. What is the next multiple of 7 after 56?

_____(2mks)

40. Find the value of

2 0

× 2 0

_____ (2mks)

END OF TERM 1 2020

PHYSICAL EDUCATION

GRADE 4

1.Name four ways you can play using a ball (8 marks)

_____

_____

_____

_____

2. Name three play items used in your school (6marks)

_____

_____

_____

3. Some games are played using a ball in an organised given number of players. Name three of these games (6marks)

_____

_____

_____

4. Draw the following (6marks)

A ball

A bean bag

5. You have been told by your P.E teacher to make a ball at home. Name three materials that you can use to make your own ball (6 marks)

_____

_____

_____

6. Before any activity taking place in the field one should perform some warm up exercises. Name four examples of warm activities carried out by your P.E teacher during P.E lesson. (8marks)

_____

_____

_____

_____

7. Name two parts of your body that can be used to play a ball (4marks)

_____

_____

8. Paul wanted to participate in athletics. Name two track events that he could participate in

(4marks)

_____

_____

END OF TERM 1 2020

SCIENCE AND TECHNOLOGY

GRADE 4

a)**Read and answer the following questions** (5MARKS)

I. The green colouring matter in plants is called _____

II. Plants make their own food through a process called _____

III. The small holes found in the leaves are called _____

IV. The process of breaking down food into small particles that can be absorbed in the body is _____

V. Animals without a backbone are called _____

b) Name the four types of teeth (4marks)

_____

_____

_____

_____

c) Name any four parts of the digestive system (8marks)

_____

_____

_____

_____

d) **Match the following plants with the parts we eat** (4marks)

Spinach	seeds
Sugarcane	roots
Sweetpotato	stem
Maize	leaves

e) Name four veterbrates (4marks)

_____

_____

_____

_____

f) **Name the feeding mode of the following animals** (4marks)

Mosquitoe _____

Goat _____

g) **Read and answer the following questions** (4 marks)

I. A millipede escapes danger by _____

II. A snake moves by _____

III. Stones, rocks, hills, mountains, water and chairs are examples of _____ things.

IV. The young one of a fish is called _____

h) Draw the canine and the incisor teeth (4marks)

Incisor

Canine

i)**Answer the following questions** (3marks)

a) Harmful substances found in the environment are called _____

b) Digested food is absorbed in the _____

c) Which type of teeth is used for biting and cutting _____

j) Name two air pollutants (4 marks)

_____

_____

k) Through the assistance of your teacher, watch a video of pupils making a home made water filter and name three items that can be used to make a home made water filter (6marks)

_____

_____

_____

END OF TERM 1 2020

SOCIAL STUDIES

GRADE 4

1.An instrument used to show direction is called _____ (2mrks)

2. The sun sets in the_____ (1mk)

3. A high flat land is called a _____ (2mrks)

<u>Study the diagram below and answer the questions</u> (10marks)

DAY	MORNING	AFTERNOON
MONDAY		
TUESDAY		
WEDNESDAY		
THURSDAY		
FRIDAY		
SATURDAY		
SUNDAY		

4. The above diagram is called a _____

5. Which day did the pupils wear gumboots in the morning? _____

6 The weather on Thursday was _____

7. Which day was sunny throughout? _____

8. The best day for winnowing was _____

9. A representation of a large area on a small flat surface is called _____ (1mark)

10. Name **two** social insects (4marks)

_____

_____

11. Identify and name any three physical features (6marks)

_____

_____

_____

12. Your social studies teacher has asked you to draw a map. Name any three important elements that are supposed to be in your map (6marks)

_____

_____

_____

13. Kenya is made up 47 counties. Name any 3 counties you know (6marks)

_____

_____

_____

14. The head of a given country is called a _____ (1mk)

15. I live in _____ county (1mk)

16. The green color found in the national flag represents _____ (1mk)

17. People who kill our wild animals are called _____ (1mk)

18.Draw a compass direction and show the 4 main cardinal points (8marks)

DIGITALIBRARY

OFFER! OFFER! GET 5 COMPLETE SETS OF EXAMS FOR EACH CLASS @ 100 SHILLINGS ONLY

NB: EACH SET HAS ALL SUBJECTS AND MARKING SCHEMES CALL 0743505350

ALSO AVAILABLE: ***SUMMARIZED NOTES FOR ALL CLASSES ALL SUBJECTS, KCPE/KCSE PAST PAPERS 2000-2019 WITH MARKING SCHEMES, POWERPOINTS AND ANIMATIONS AND SETBOOKS DVDS.*** **0743505350**