What was the total rents per family-friends movies category ?

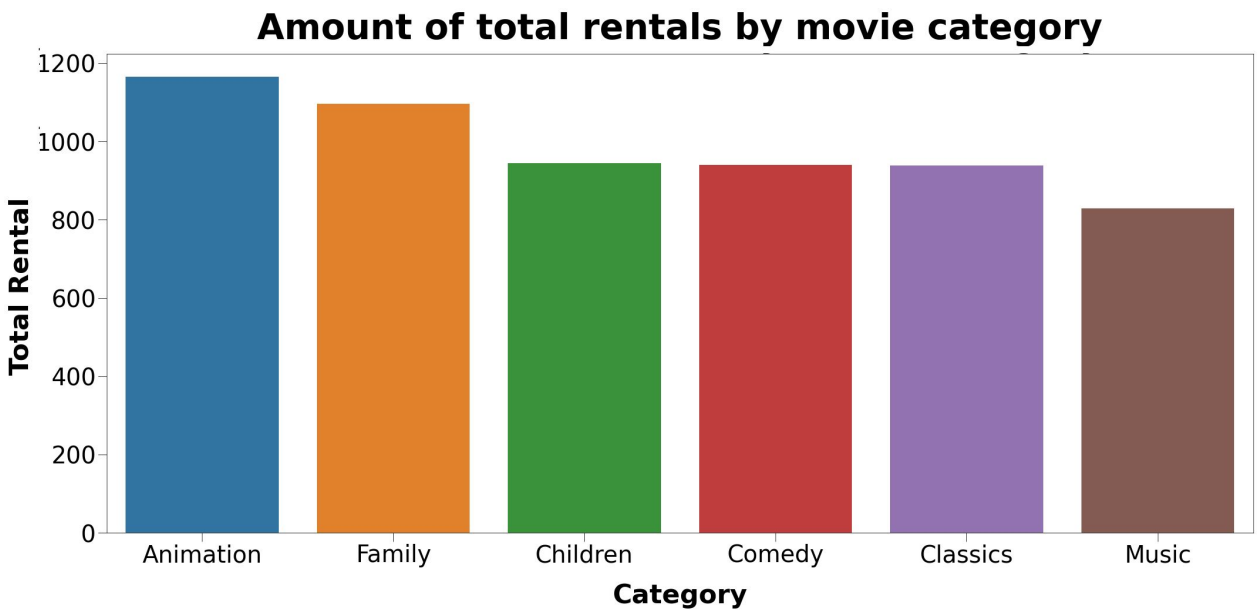

According to the graph, the category of Animation film was the most rented with 1166 in total and the lowest rented was the Music category with 830 in total.

What was the total payments done by the Top 10 paying customers during 2007 ?

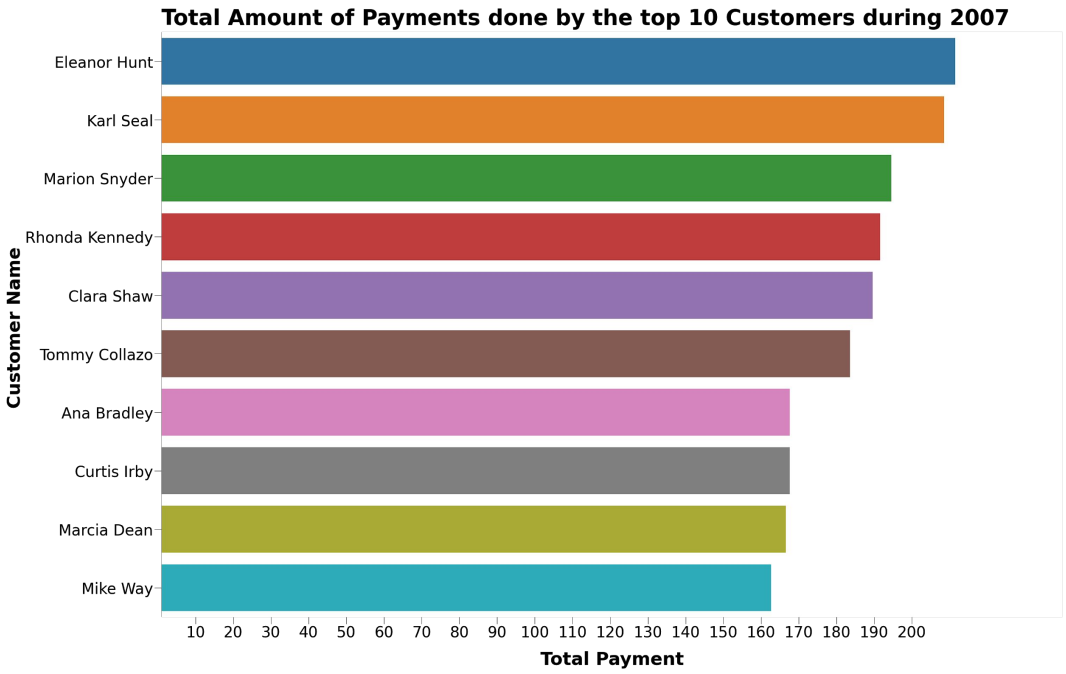

According to the graph, Eleanor Hunt was the customer who spent the most during 2007 , spending around US$ 210. And the customer Mike Way had the 10th place spending around US$160.

How the two stores compare in their count of rental orders during every month for all the years?

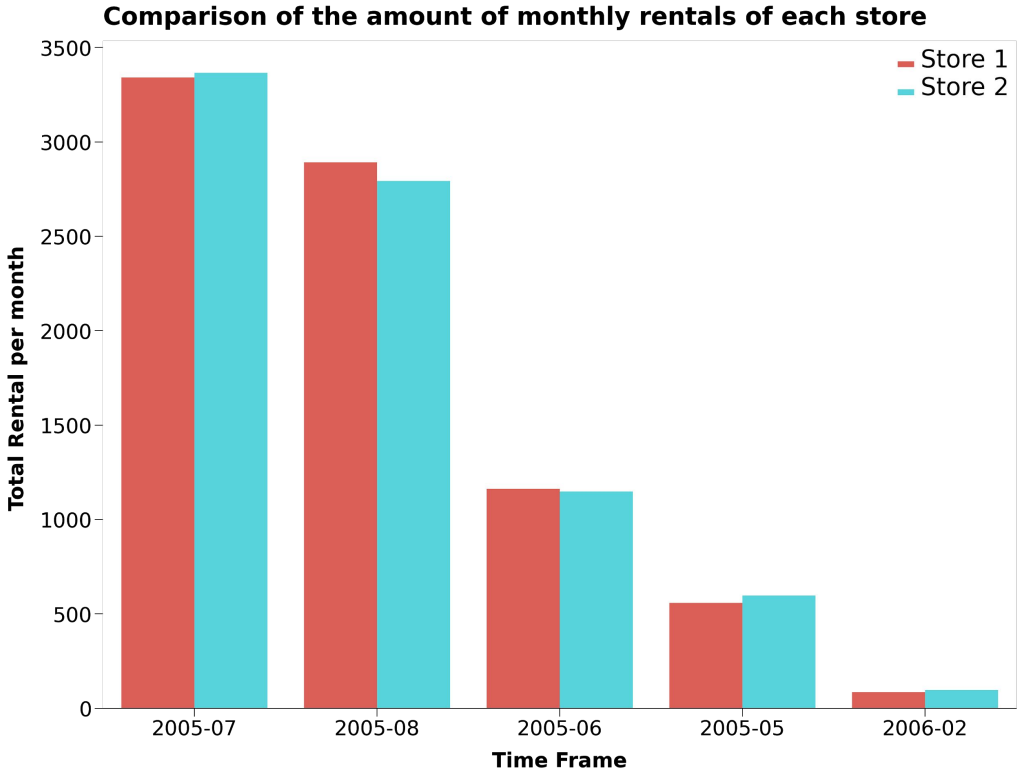

According to the graph, Store 2 has done more movie rentals on 2005-07, 2005-05 and 2006-02. And Store 1 has done more movie rentals on 2005-08, 2005-06. It is possible to say that both stores had been renting movies in a very similar amount during this period.

What´s the percentile distribution for the length of the rental duration for this family friend movies?

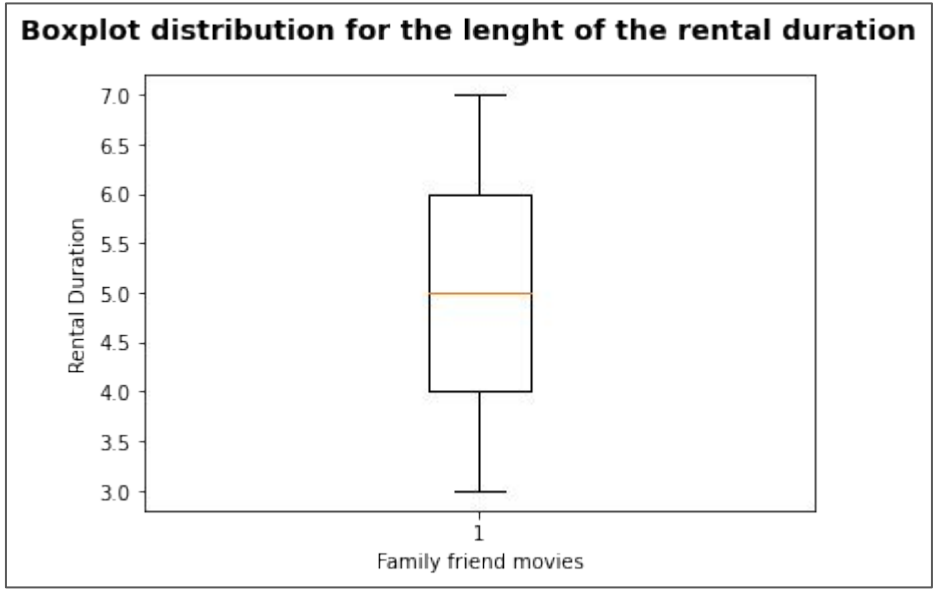

According to the boxplot graph, it is possible to observe a representation of the distribution of the length of the rental duration for the “family friend” movies. The following categories are considered family movies and were used for the analysis: Animation, Children, Classics, Comedy, Family and Music. The median is 5 days.