Chapter 3

Boolean Algebra and Digital Logic

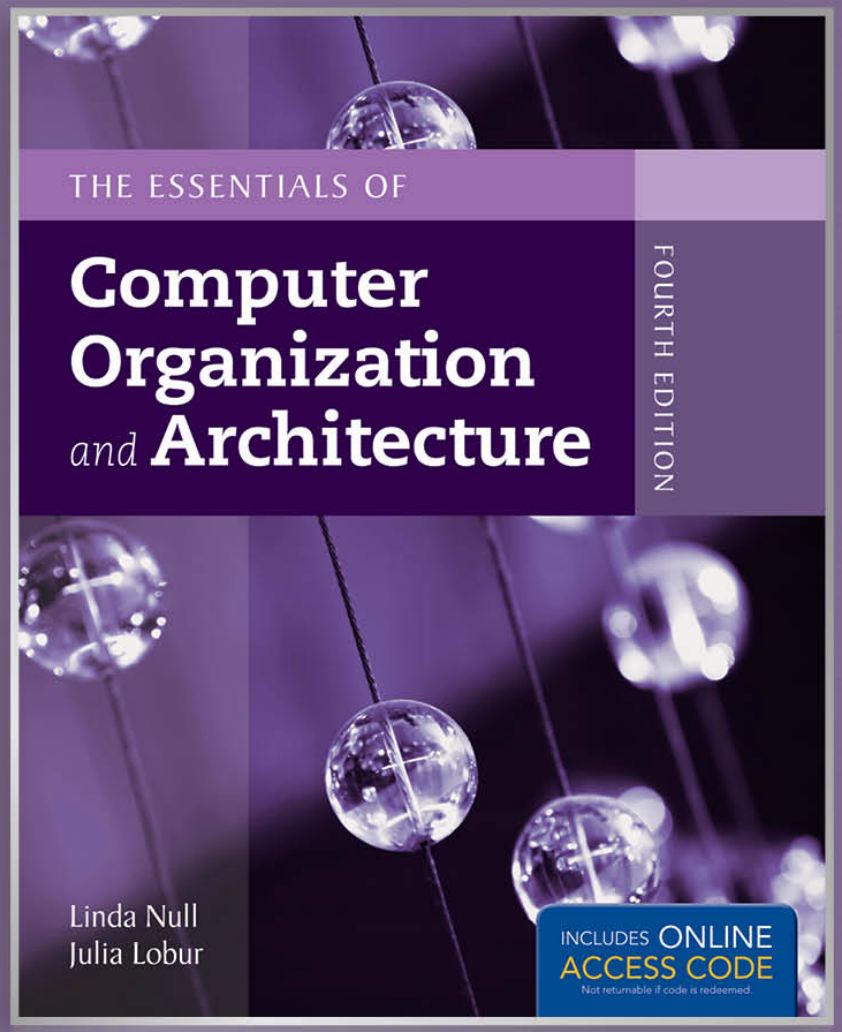

© Odua Images/ShutterStock, Inc. Copyright © 2014 by Jones & Bartlett Learning, LLC an Ascend Learning Company
www.jblearning.com

Chapter 3 Objectives

- Understand the relationship between Boolean logic and digital computer circuits.
- Learn how to design simple logic circuits.
- Understand how digital circuits work together to form complex computer systems.

© Odua Images/ShutterStock, Inc. Copyright © 2014 by Jones & Bartlett Learning, LLC an Ascend Learning Company
www.jblearning.com

3.1 Introduction

- In the latter part of the nineteenth century, George Boole incensed philosophers and mathematicians alike when he suggested that logical thought could be represented through mathematical equations.
  - *How dare anyone suggest that human thought could be encapsulated and manipulated like an algebraic formula?*
- Computers, as we know them today, are implementations of Boole's *Laws of Thought*.
  - John Atanasoff and Claude Shannon were among the first to see this connection.

© Odua Images/ShutterStock, Inc. Copyright © 2014 by Jones & Bartlett Learning, LLC an Ascend Learning Company
www.jblearning.com

3.1 Introduction

- In the middle of the twentieth century, computers were commonly known as “thinking machines” and “electronic brains.”
  - Many people were fearful of them.
- Nowadays, we rarely ponder the relationship between electronic digital computers and human logic. Computers are accepted as part of our lives.
  - Many people, however, are still fearful of them.
- In this chapter, you will learn the simplicity that constitutes the essence of the machine.

© Odua Images/ShutterStock, Inc. Copyright © 2014 by Jones & Bartlett Learning, LLC an Ascend Learning Company
www.jblearning.com

3.2 Boolean Algebra

- Boolean algebra is a mathematical system for the manipulation of variables that can have one of two values.
  - In formal logic, these values are "true" and "false."
  - In digital systems, these values are "on" and "off," 1 and 0, or "high" and "low."
- Boolean expressions are created by performing operations on Boolean variables.
  - Common Boolean operators include AND, OR, and NOT.

© Odua Images/ShutterStock, Inc. Copyright © 2014 by Jones & Bartlett Learning, LLC an Ascend Learning Company
www.jblearning.com

3.2 Boolean Algebra

- A Boolean operator can be completely described using a truth table.
- The truth table for the Boolean operators AND and OR are shown at the right.
- The AND operator is also known as a Boolean product. The OR operator is the Boolean sum.

X AND Y

X	Y	XY
0	0	0
0	1	0
1	0	0
1	1	1

X OR Y

X	Y	X+Y
0	0	0
0	1	1
1	0	1
1	1	1

© Odua Images/ShutterStock, Inc. Copyright © 2014 by Jones & Bartlett Learning, LLC an Ascend Learning Company
www.jblearning.com

3.2 Boolean Algebra

- The truth table for the Boolean NOT operator is shown at the right.
- The NOT operation is most often designated by a prime mark (x'). It is sometimes indicated by an overbar ($\overline{x}$) or an "elbow" ($\neg x$).

NOT x

x	x′
0	1
1	0

© Odua Images/ShutterStock, Inc. Copyright © 2014 by Jones & Bartlett Learning, LLC an Ascend Learning Company
www.jblearning.com

3.2 Boolean Algebra

- A Boolean function has:
  - At least one Boolean variable,
  - At least one Boolean operator, and
  - At least one input from the set {0,1}.
- It produces an output that is also a member of the set {0,1}.

Now you know why the binary numbering system is so handy in digital systems.

© Odua Images/ShutterStock, Inc. Copyright © 2014 by Jones & Bartlett Learning, LLC an Ascend Learning Company
www.jblearning.com

3.2 Boolean Algebra

- The truth table for the Boolean function:

$$F(x,y,z) = xz' + y$$

is shown at the right.

- To make evaluation of the Boolean function easier, the truth table contains extra (shaded) columns to hold evaluations of subparts of the function.

$$F(x,y,z) = xz' + y$$

x	y	z	z'	xz'	xz' + y
0	0	0	1	0	0
0	0	1	0	0	0
0	1	0	1	0	1
0	1	1	0	0	1
1	0	0	1	1	1
1	0	1	0	0	0
1	1	0	1	1	1
1	1	1	0	0	1

© Odua Images/ShutterStock, Inc. Copyright © 2014 by Jones & Bartlett Learning, LLC an Ascend Learning Company
www.jblearning.com

3.2 Boolean Algebra

- As with common arithmetic, Boolean operations have rules of precedence.
- The NOT operator has highest priority, followed by AND and then OR.
- This is how we chose the (shaded) function subparts in our table.

$$F(x,y,z) = xz' + y$$

x	y	z	z'	xz'	xz' + y
0	0	0	1	0	0
0	0	1	0	0	0
0	1	0	1	0	1
0	1	1	0	0	1
1	0	0	1	1	1
1	0	1	0	0	0
1	1	0	1	1	1
1	1	1	0	0	1

© Odua Images/ShutterStock, Inc. Copyright © 2014 by Jones & Bartlett Learning, LLC an Ascend Learning Company
www.jblearning.com

3.2 Boolean Algebra

- Digital computers contain circuits that implement Boolean functions.
- The simpler that we can make a Boolean function, the smaller the circuit that will result.
  - Simpler circuits are cheaper to build, consume less power, and run faster than complex circuits.
- With this in mind, we always want to reduce our Boolean functions to their simplest form.
- There are a number of Boolean identities that help us to do this.

© Odua Images/ShutterStock, Inc. Copyright © 2014 by Jones & Bartlett Learning, LLC an Ascend Learning Company
www.jblearning.com

3.2 Boolean Algebra

- Most Boolean identities have an AND (product) form as well as an OR (sum) form. We give our identities using both forms. Our first group is rather intuitive:

Identity Name	AND Form	OR Form
Identity Law	$1x = x$	$0 + x = x$
Null Law	$0x = 0$	$1 + x = 1$
Idempotent Law	$xx = x$	$x + x = x$
Inverse Law	$xx' = 0$	$x + x' = 1$

© Odua Images/ShutterStock, Inc. Copyright © 2014 by Jones & Bartlett Learning, LLC an Ascend Learning Company
www.jblearning.com

3.2 Boolean Algebra

- Our second group of Boolean identities should be familiar to you from your study of algebra:

Identity Name	AND Form	OR Form
Commutative Law	$xy = yx$	$x+y = y+x$
Associative Law	$(xy)z = x(yz)$	$(x+y)+z = x + (y+z)$
Distributive Law	$x+yz = (x+y)(x+z)$	$x(y+z) = xy+xz$

© Odua Images/ShutterStock, Inc. Copyright © 2014 by Jones & Bartlett Learning, LLC an Ascend Learning Company
www.jblearning.com

3.2 Boolean Algebra

- Our last group of Boolean identities are perhaps the most useful.
- If you have studied set theory or formal logic, these laws are also familiar to you.

Identity Name	AND Form	OR Form
Absorption Law	$x(x+y) = x$	$x + xy = x$
DeMorgan's Law	$(xy) = x' + y'$	$(x+y)' = x'y'$
Double Complement Law	$(x)'' = x$	

© Odua Images/ShutterStock, Inc. Copyright © 2014 by Jones & Bartlett Learning, LLC an Ascend Learning Company
www.jblearning.com

3.2 Boolean Algebra

- We can use Boolean identities to simplify:

$$F(x,y,z) = xy + x'z + yz$$

$$
\begin{aligned}
F(x,y,z) &= xy + x'z + yz \\
&= xy + x'z + yz(1) && \text{(Identity)} \\
&= xy + x'z + yz(x + x') && \text{(Inverse)} \\
&= xy + x'z + (yz)x + (yz)x' && \text{(Distributive)} \\
&= xy + x'z + x(yz) + x'(zy) && \text{(Commutative)} \\
&= xy + x'z + (xy)z + (x'z)y && \text{(Associative twice)} \\
&= xy + (xy)z + x'z + (x'z)y && \text{(Commutative)} \\
&= xy(1 + z) + x'z(1 + y) && \text{(Distributive)} \\
&= xy(1) + x'z(1) && \text{(Null)} \\
&= xy + x'z && \text{(Identity)}
\end{aligned}
$$

© Odua Images/ShutterStock, Inc. Copyright © 2014 by Jones & Bartlett Learning, LLC an Ascend Learning Company
www.jblearning.com

3.2 Boolean Algebra

- Sometimes it is more economical to build a circuit using the complement of a function (and complementing its result) than it is to implement the function directly.
- DeMorgan's law provides an easy way of finding the complement of a Boolean function.
- Recall DeMorgan's law states:

$$(xy)' = x' + y' \quad \text{and} \quad (x + y)' = x'y'$$

© Odua Images/ShutterStock, Inc. Copyright © 2014 by Jones & Bartlett Learning, LLC an Ascend Learning Company
www.jblearning.com

3.2 Boolean Algebra

- DeMorgan's law can be extended to any number of variables.
- Replace each variable by its complement and change all ANDs to ORs and all ORs to ANDs.
- Thus, we find the the complement of:

$$F(x,y,z) = (xy) + (x'y) + (xz')$$

is:

$$\begin{aligned} F'(x,y,z) &= ((xy) + (x'y) + (xz'))' \\ &= (xy)'(x'y)'(xz')' \\ &= (x' + y')(x + y')(x' + z) \end{aligned}$$

© Odua Images/ShutterStock, Inc. Copyright © 2014 by Jones & Bartlett Learning, LLC an Ascend Learning Company
www.jblearning.com

3.2 Boolean Algebra

- Through our exercises in simplifying Boolean expressions, we see that there are numerous ways of stating the same Boolean expression.
  - These "synonymous" forms are *logically equivalent.*
  - Logically equivalent expressions have identical truth tables.
- In order to eliminate as much confusion as possible, designers express Boolean functions in *standardized* or *canonical* form.

© Odua Images/ShutterStock, Inc. Copyright © 2014 by Jones & Bartlett Learning, LLC an Ascend Learning Company
www.jblearning.com

3.2 Boolean Algebra

- There are two canonical forms for Boolean expressions: sum-of-products and product-of-sums.
  - Recall the Boolean product is the AND operation and the Boolean sum is the OR operation.
- In the sum-of-products form, ANDed variables are ORed together.
  - For example: $F(x,y,z) = xy + xz + yz$
- In the product-of-sums form, ORed variables are ANDed together:
  - For example: $F(x,y,z) = (x+y)(x+z)(y+z)$

© Odua Images/ShutterStock, Inc. Copyright © 2014 by Jones & Bartlett Learning, LLC an Ascend Learning Company
www.jblearning.com

3.2 Boolean Algebra

- It is easy to convert a function to sum-of-products form using its truth table.
- We are interested in the values of the variables that make the function true (=1).
- Using the truth table, we list the values of the variables that result in a true function value.
- Each group of variables is then ORed together.

$$F(x,y,z) = xz' + y$$

x	y	z	xz'+ y
0	0	0	0
0	0	1	0
0	1	0	1
0	1	1	1
1	0	0	1
1	0	1	0
1	1	0	1
1	1	1	1

© Odua Images/ShutterStock, Inc. Copyright © 2014 by Jones & Bartlett Learning, LLC an Ascend Learning Company
www.jblearning.com

3.2 Boolean Algebra

- The sum-of-products form for our function is:

$$F(x,y,z) = (x'yz') + (x'yz) + (xy'z') + (xyz') + (xyz)$$

$$F(x,y,z) = xz' + y$$

x	y	z	xz'+ y
0	0	0	0
0	0	1	0
0	1	0	1
0	1	1	1
1	0	0	1
1	0	1	0
1	1	0	1
1	1	1	1

We note that this function is not in simplest terms. Our aim is only to rewrite our function in canonical sum-of-products form.

© Odua Images/ShutterStock, Inc. Copyright © 2014 by Jones & Bartlett Learning, LLC an Ascend Learning Company
www.jblearning.com

3.3 Logic Gates

- We have looked at Boolean functions in abstract terms.
- In this section, we see that Boolean functions are implemented in digital computer circuits called gates.
- A gate is an electronic device that produces a result based on two or more input values.
  - In reality, gates consist of one to six transistors, but digital designers think of them as a single unit.
  - Integrated circuits contain collections of gates suited to a particular purpose.

© Odua Images/ShutterStock, Inc. Copyright © 2014 by Jones & Bartlett Learning, LLC an Ascend Learning Company
www.jblearning.com

3.3 Logic Gates

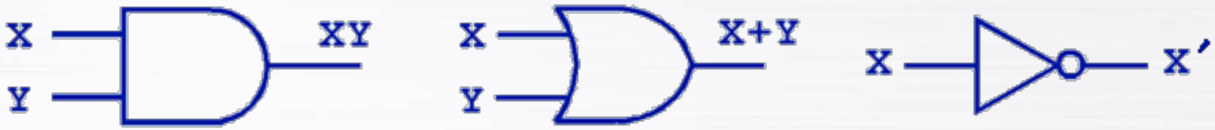

- The three simplest gates are the AND, OR, and NOT gates.

X AND Y

X	Y	XY
0	0	0
0	1	0
1	0	0
1	1	1

X OR Y

X	Y	X+Y
0	0	0
0	1	1
1	0	1
1	1	1

NOT X

X	X′
0	1
1	0

- They correspond directly to their respective Boolean operations, as you can see by their truth tables.

© Odua Images/ShutterStock, Inc. Copyright © 2014 by Jones & Bartlett Learning, LLC an Ascend Learning Company
www.jblearning.com

3.3 Logic Gates

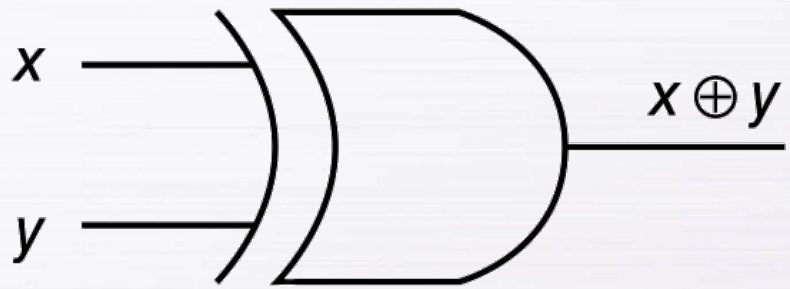

- Another very useful gate is the exclusive OR (XOR) gate.
- The output of the XOR operation is true only when the values of the inputs differ.

X XOR Y

X	Y	X ⊕ Y
0	0	0
0	1	1
1	0	1
1	1	0

Note the special symbol ⊕ for the XOR operation.

© Odua Images/ShutterStock, Inc. Copyright © 2014 by Jones & Bartlett Learning, LLC an Ascend Learning Company
www.jblearning.com

3.3 Logic Gates

- NAND and NOR are two very important gates. Their symbols and truth tables are shown at the right.

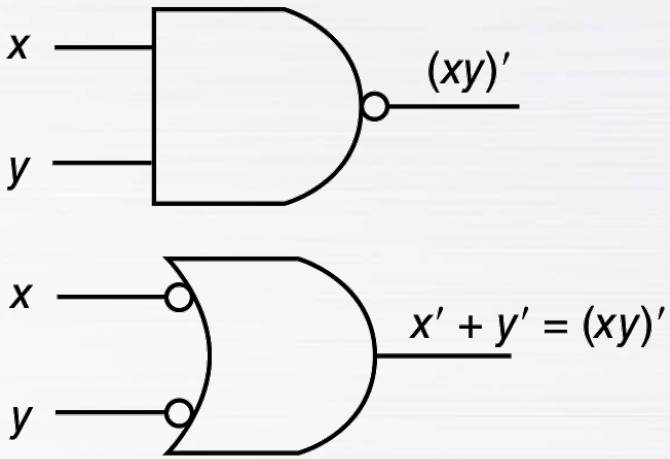

X NAND Y

X	Y	X NAND Y
0	0	1
0	1	1
1	0	1
1	1	0

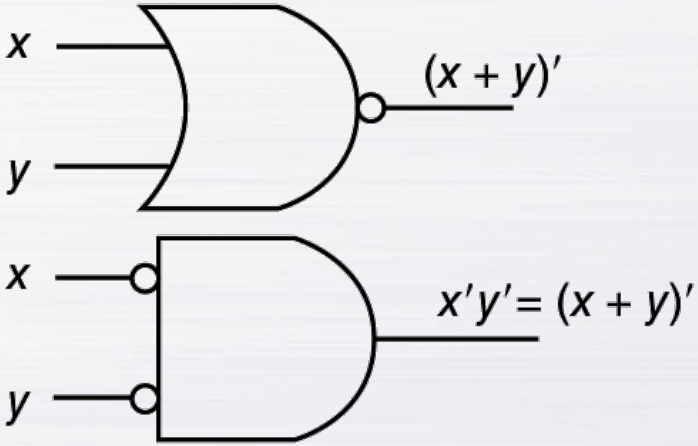

X NOR Y

X	Y	X NOR Y
0	0	1
0	1	0
1	0	0
1	1	0

© Odua Images/ShutterStock, Inc. Copyright © 2014 by Jones & Bartlett Learning, LLC an Ascend Learning Company
www.jblearning.com

3.3 Logic Gates

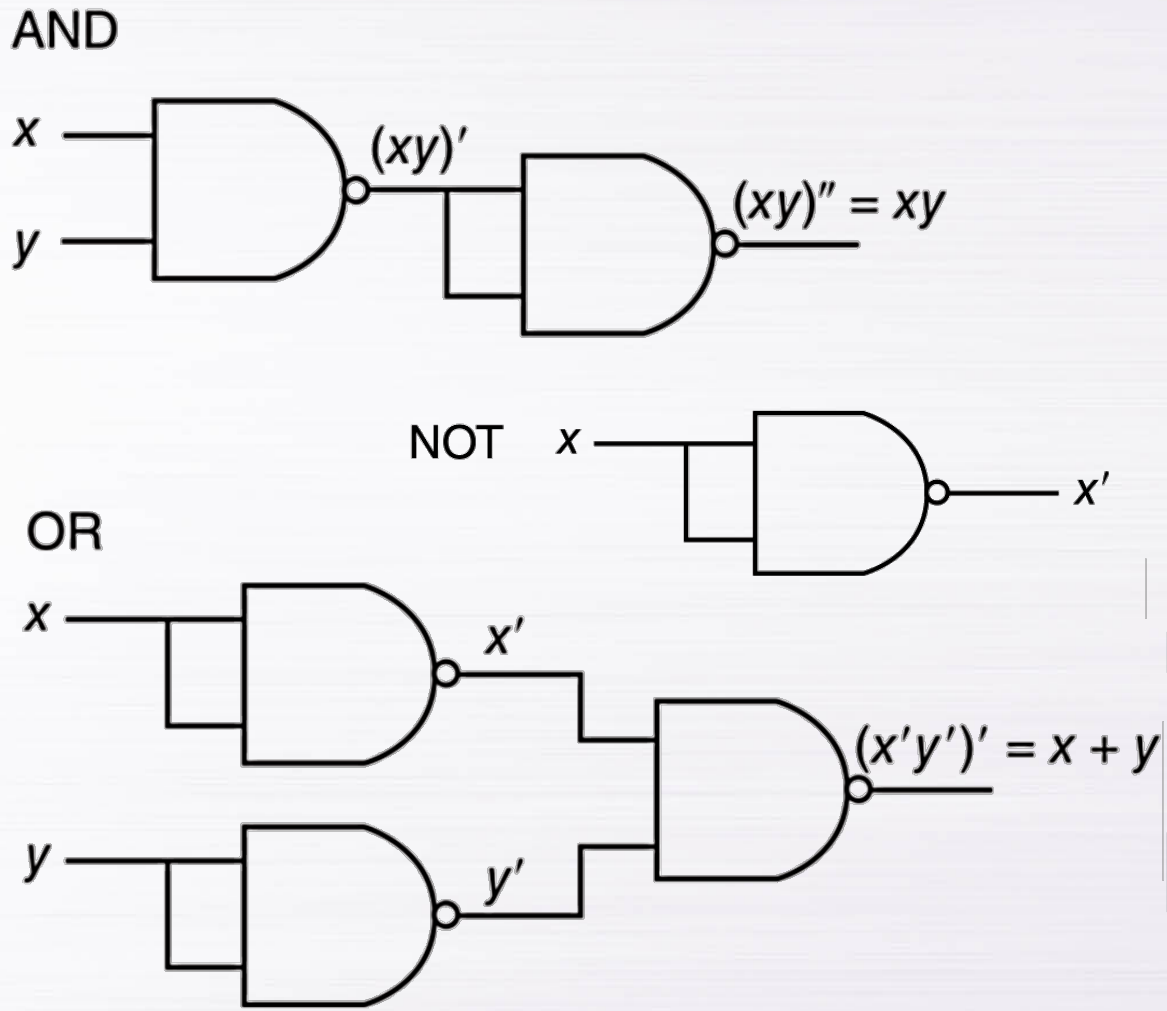

- NAND and NOR are known as *universal gates* because they are inexpensive to manufacture and any Boolean function can be constructed using only NAND or only NOR gates.

© Odua Images/ShutterStock, Inc. Copyright © 2014 by Jones & Bartlett Learning, LLC an Ascend Learning Company
www.jblearning.com

3.3 Logic Gates

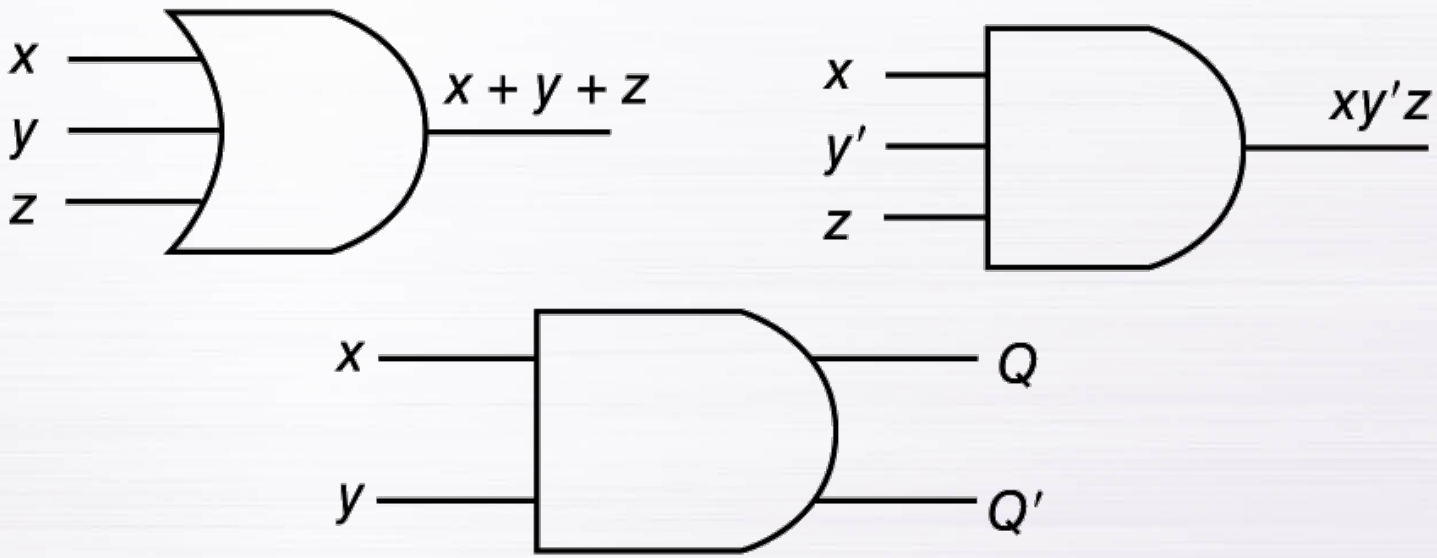

- Gates can have multiple inputs and more than one output.
  - A second output can be provided for the complement of the operation.
  - We'll see more of this later.

© Odua Images/ShutterStock, Inc. Copyright © 2014 by Jones & Bartlett Learning, LLC an Ascend Learning Company
www.jblearning.com

3.4 Digital Components

- The main thing to remember is that combinations of gates implement Boolean functions.

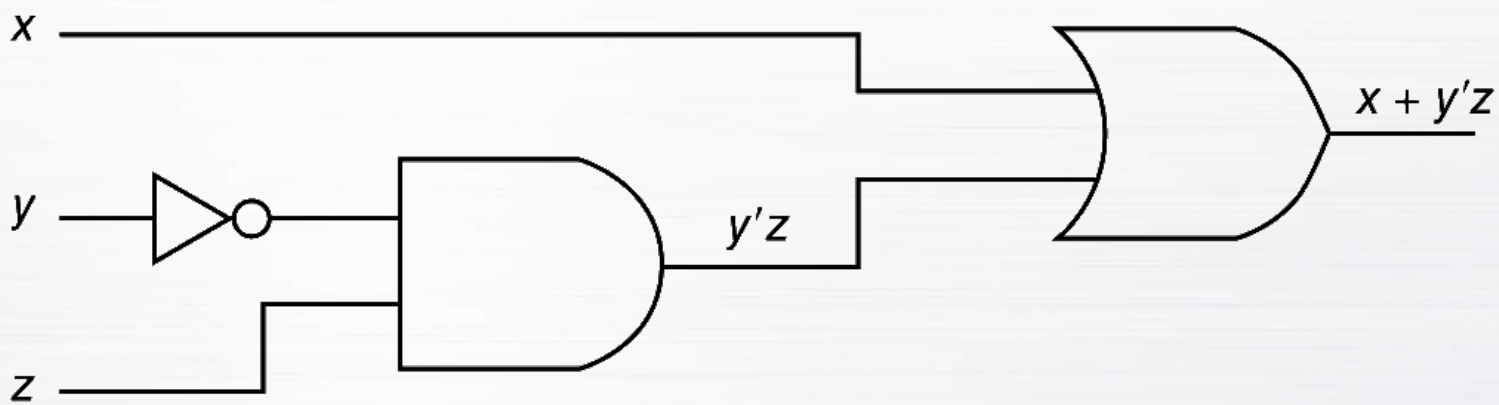

- The circuit below implements the Boolean function **F(x,y,z) = x + y′z**:

We simplify our Boolean expressions so that we can create simpler circuits.

© Odua Images/ShutterStock, Inc. Copyright © 2014 by Jones & Bartlett Learning, LLC an Ascend Learning Company
www.jblearning.com

3.4 Digital Components

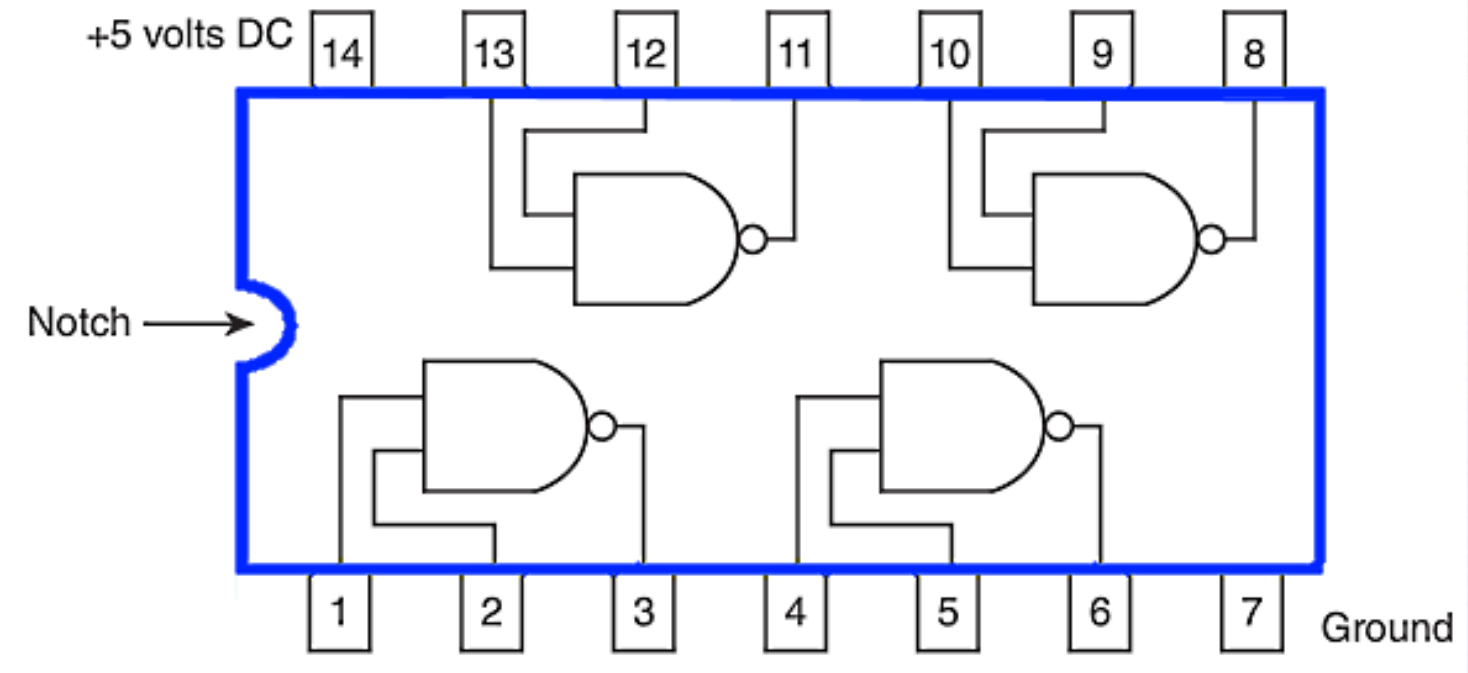

- Standard digital components are combined into single integrated circuit packages.
- Boolean logic can be used to implement the desired functions.

© Odua Images/ShutterStock, Inc. Copyright © 2014 by Jones & Bartlett Learning, LLC an Ascend Learning Company
www.jblearning.com

3.4 Digital Components

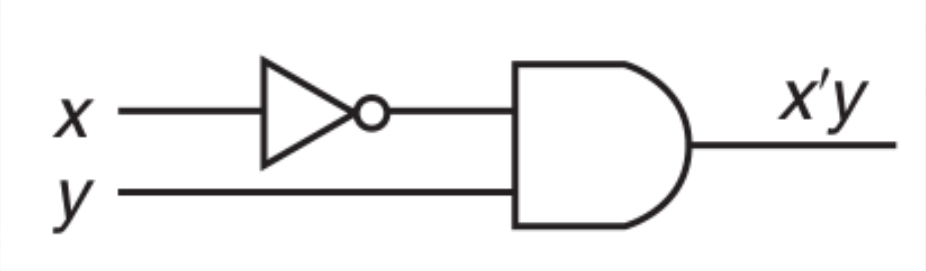

- The Boolean circuit:

- Can be rendered using only NAND gates as:

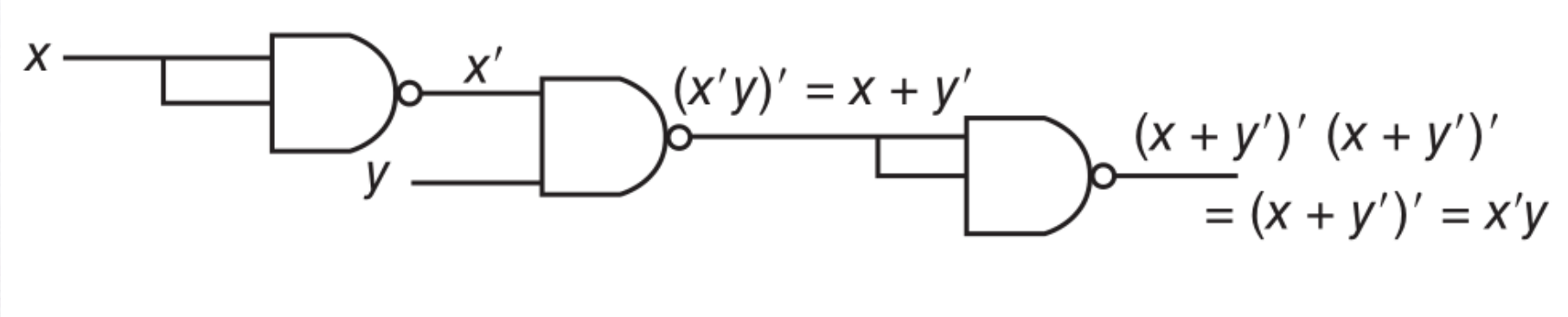

© Odua Images/ShutterStock, Inc. Copyright © 2014 by Jones & Bartlett Learning, LLC an Ascend Learning Company
www.jblearning.com

3.4 Digital Components

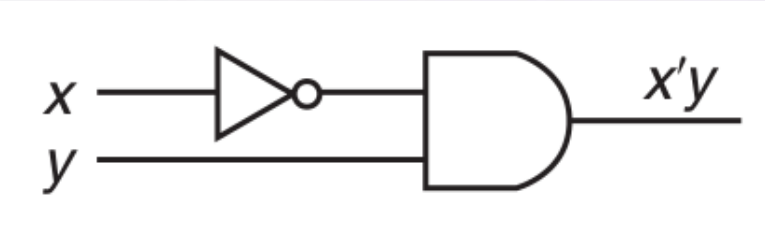

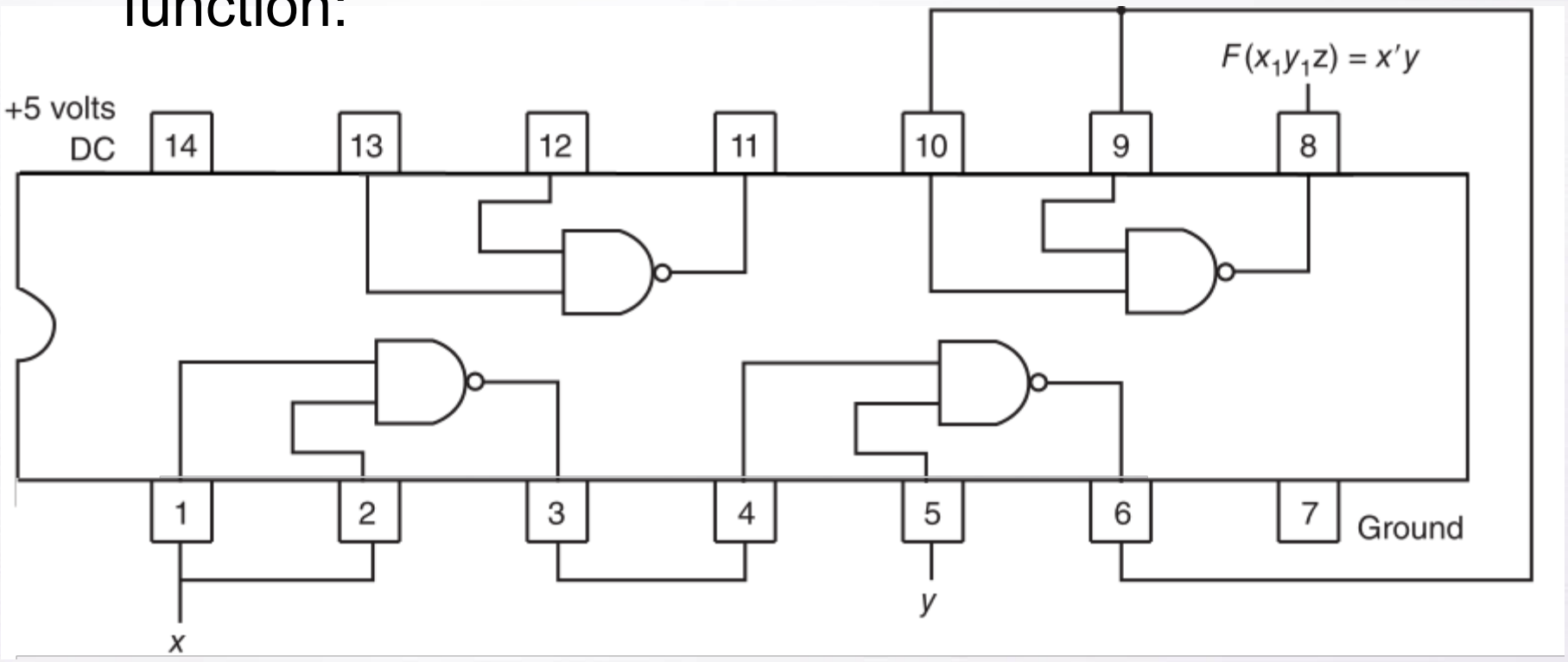

- So we can wire the pre-packaged circuit to implement our function:

© Odua Images/ShutterStock, Inc. Copyright © 2014 by Jones & Bartlett Learning, LLC an Ascend Learning Company
www.jblearning.com

3.4 Digital Components

- Boolean logic is used to solve practical problems.
- Expressed in terms of Boolean logic practical problems can be expressed by truth tables.
- Truth tables can be readily rendered into Boolean logic circuits.

© Odua Images/ShutterStock, Inc. Copyright © 2014 by Jones & Bartlett Learning, LLC an Ascend Learning Company
www.jblearning.com

3.4 Digital Components

- Suppose we are to design a logic circuit to determine the best time to plant a garden.
- We consider three factors (inputs):
- (1) time, where 0 represents day and 1 represents evening;
- (2) moon phase, where 0 represents not full and 1 represents full; and
- (3) temperature, where 0 represents 45°F and below, and 1 represents over 45°F.
- We determine that the best time to plant a garden is during the evening with a full moon.

© Odua Images/ShutterStock, Inc. Copyright © 2014 by Jones & Bartlett Learning, LLC an Ascend Learning Company
www.jblearning.com

3.4 Digital Components

- This results in the following truth table:

Time (x)	Moon (y)	Temperature (z)	Plant?
0	0	0	0
0	0	1	0
0	1	0	0
0	1	1	0
1	0	0	0
1	0	1	0
1	1	0	1
1	1	1	1

© Odua Images/ShutterStock, Inc. Copyright © 2014 by Jones & Bartlett Learning, LLC an Ascend Learning Company
www.jblearning.com

3.4 Digital Components

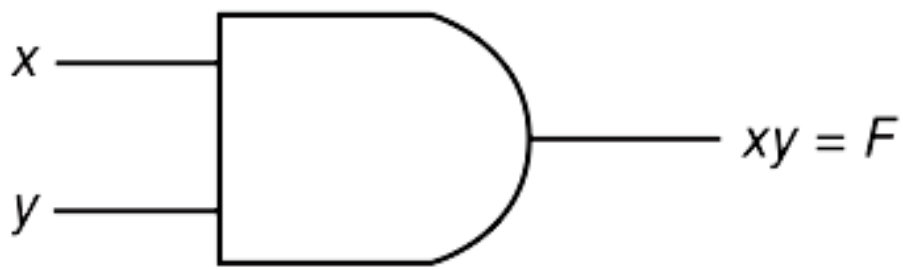

- From the truth table, we derive the circuit:

Time (x)	Moon (y)	Temperature (z)	Plant?
0	0	0	0
0	0	1	0
0	1	0	0
0	1	1	0
1	0	0	0
1	0	1	0
1	1	0	1
1	1	1	1

$$F(x,y,z) = xyz' + xyz = xy$$

© Odua Images/ShutterStock, Inc. Copyright © 2014 by Jones & Bartlett Learning, LLC an Ascend Learning Company
www.jblearning.com

3.5 Combinational Circuits

- We have designed a circuit that implements the Boolean function: $F(X,Y,Z) = X+Y'Z$
- This circuit is an example of a *combinational logic* circuit.
- Combinational logic circuits produce a specified output (almost) at the instant when input values are applied.
  - In a later section, we will explore circuits where this is not the case.

© Odua Images/ShutterStock, Inc. Copyright © 2014 by Jones & Bartlett Learning, LLC an Ascend Learning Company
www.jblearning.com

3.5 Combinational Circuits

- Combinational logic circuits give us many useful devices.
- One of the simplest is the *half adder*, which finds the sum of two bits.
- We can gain some insight as to the construction of a half adder by looking at its truth table, shown at the right.

Inputs		Outputs	
X	Y	Sum	Carry
0	0	0	0
0	1	1	0
1	0	1	0
1	1	0	1

© Odua Images/ShutterStock, Inc. Copyright © 2014 by Jones & Bartlett Learning, LLC an Ascend Learning Company
www.jblearning.com

3.5 Combinational Circuits

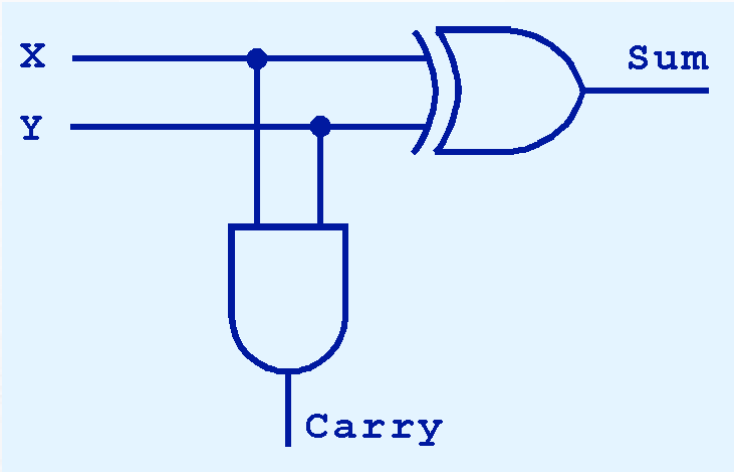

- As we see, the sum can be found using the XOR operation and the carry using the AND operation.

Inputs		Outputs	
X	Y	Sum	Carry
0	0	0	0
0	1	1	0
1	0	1	0
1	1	0	1

© Odua Images/ShutterStock, Inc. Copyright © 2014 by Jones & Bartlett Learning, LLC an Ascend Learning Company
www.jblearning.com

3.5 Combinational Circuits

- We can change our half adder into to a full adder by including gates for processing the carry bit.
- The truth table for a full adder is shown at the right.

Inputs			Outputs	
X	Y	Carry In	Sum	Carry Out
0	0	0	0	0
0	0	1	1	0
0	1	0	1	0
0	1	1	0	1
1	0	0	1	0
1	0	1	0	1
1	1	0	0	1
1	1	1	1	1

© Odua Images/ShutterStock, Inc. Copyright © 2014 by Jones & Bartlett Learning, LLC an Ascend Learning Company
www.jblearning.com

3.5 Combinational Circuits

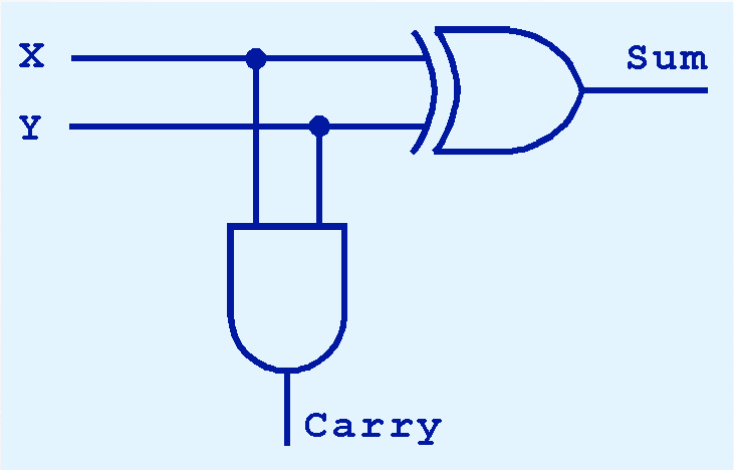

- How can we change the half adder shown below to make it a full adder?

Inputs			Outputs	
X	Y	Carry In	Sum	Carry Out
0	0	0	0	0
0	0	1	1	0
0	1	0	1	0
0	1	1	0	1
1	0	0	1	0
1	0	1	0	1
1	1	0	0	1
1	1	1	1	1

© Odua Images/ShutterStock, Inc. Copyright © 2014 by Jones & Bartlett Learning, LLC an Ascend Learning Company
www.jblearning.com

3.5 Combinational Circuits

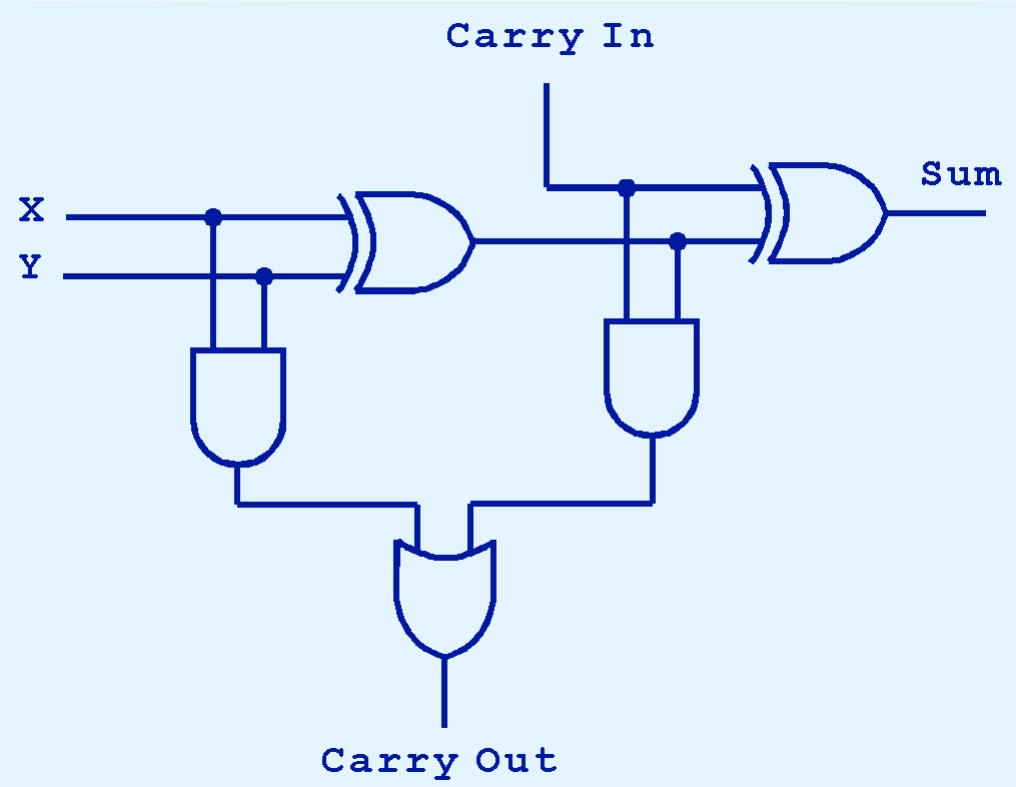

- Here's our completed full adder.

Inputs			Outputs	
X	Y	Carry In	Sum	Carry Out
0	0	0	0	0
0	0	1	1	0
0	1	0	1	0
0	1	1	0	1
1	0	0	1	0
1	0	1	0	1
1	1	0	0	1
1	1	1	1	1

© Odua Images/ShutterStock, Inc. Copyright © 2014 by Jones & Bartlett Learning, LLC an Ascend Learning Company
www.jblearning.com

3.5 Combinational Circuits

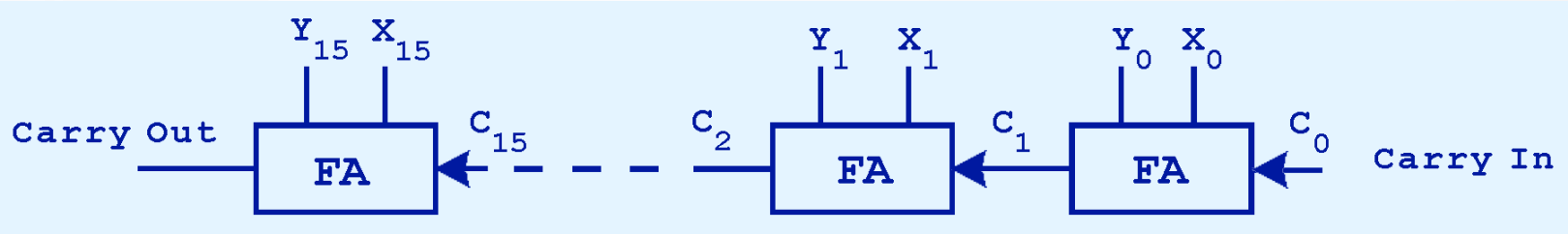

- Just as we combined half adders to make a full adder, full adders can connected in series.
- The carry bit "ripples" from one adder to the next; hence, this configuration is called a *ripple-carry adder*.

Today's systems employ more efficient adders.

© Odua Images/ShutterStock, Inc. Copyright © 2014 by Jones & Bartlett Learning, LLC an Ascend Learning Company
www.jblearning.com

3.5 Combinational Circuits

- Decoders are another important type of combinational circuit.
- Among other things, they are useful in selecting a memory location according a binary value placed on the address lines of a memory bus.
- Address decoders with *n* inputs can select any of 2^n locations.

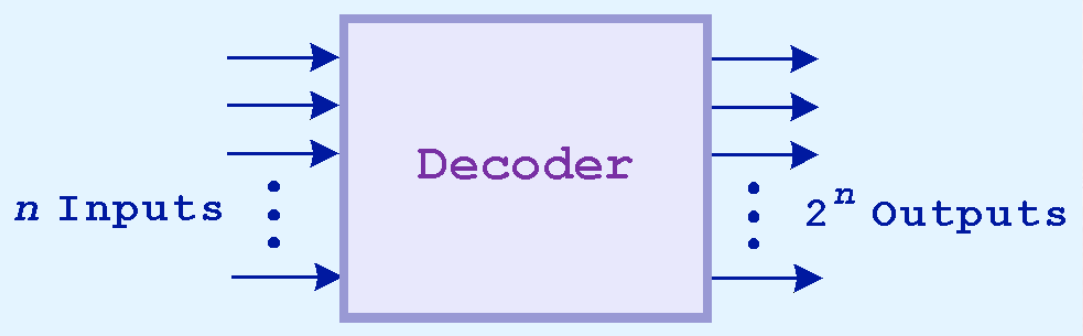

This is a block diagram for a decoder.

© Odua Images/ShutterStock, Inc. Copyright © 2014 by Jones & Bartlett Learning, LLC an Ascend Learning Company
www.jblearning.com

3.5 Combinational Circuits

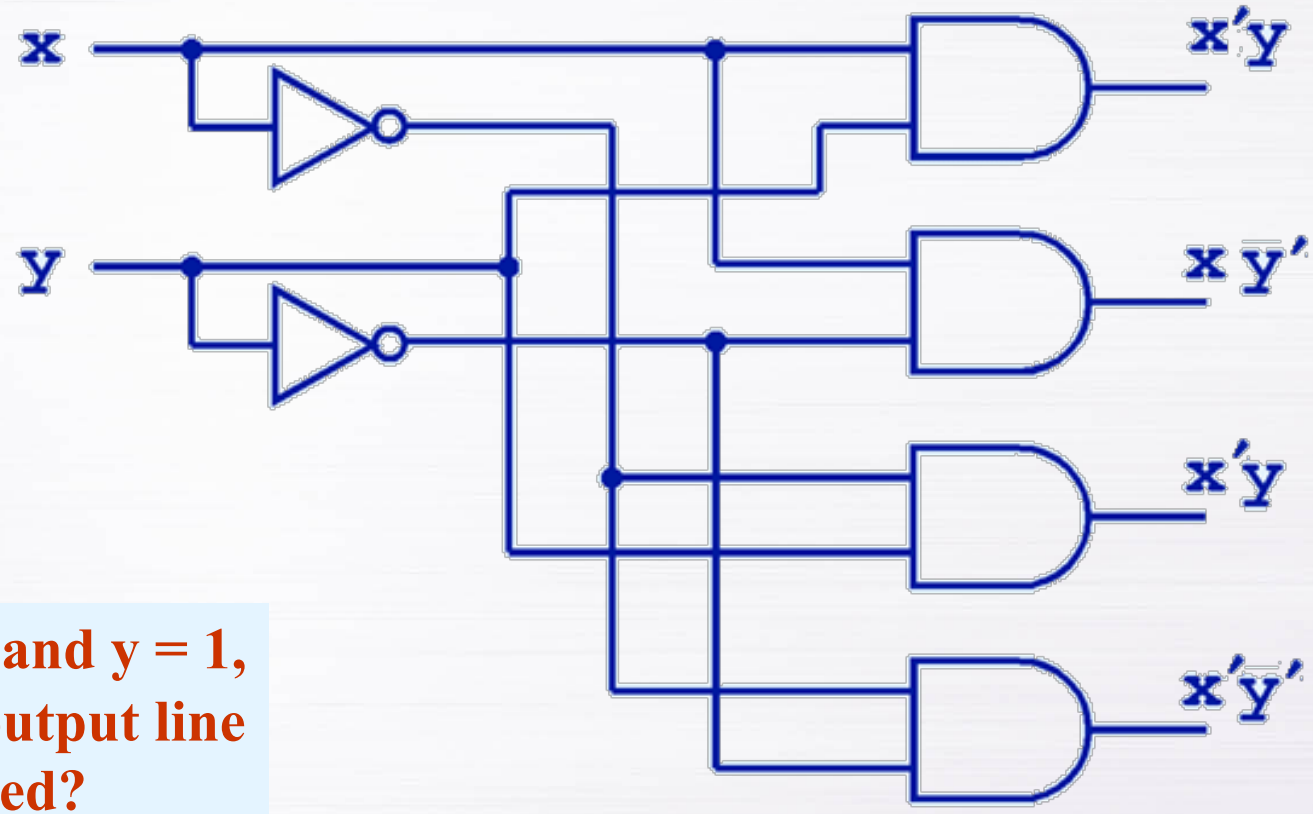

- This is what a 2-to-4 decoder looks like on the inside.

If x = 0 and y = 1, which output line is enabled?

© Odua Images/ShutterStock, Inc. Copyright © 2014 by Jones & Bartlett Learning, LLC an Ascend Learning Company
www.jblearning.com

3.5 Combinational Circuits

- A multiplexer does just the opposite of a decoder.
- It selects a single output from several inputs.
- The particular input chosen for output is determined by the value of the multiplexer's control lines.
- To be able to select among *n* inputs, $\log_2 n$ control lines are needed.

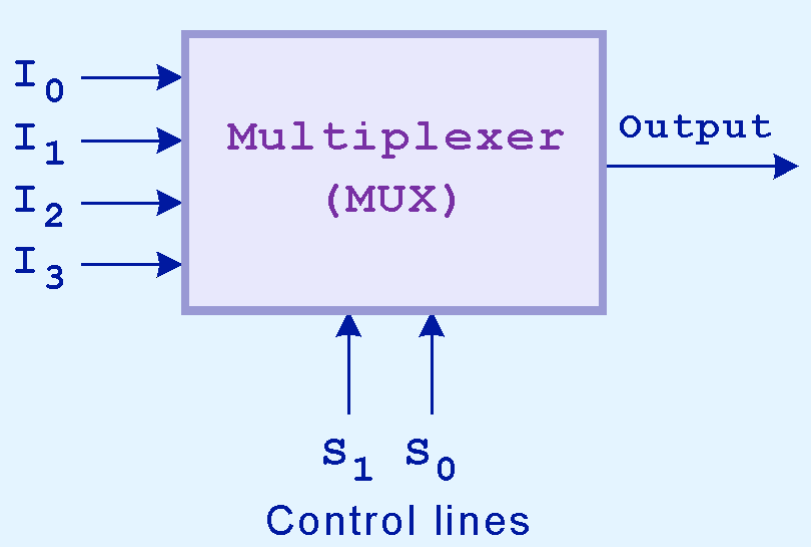

This is a block diagram for a multiplexer.

© Odua Images/ShutterStock, Inc. Copyright © 2014 by Jones & Bartlett Learning, LLC an Ascend Learning Company
www.jblearning.com

3.5 Combinational Circuits

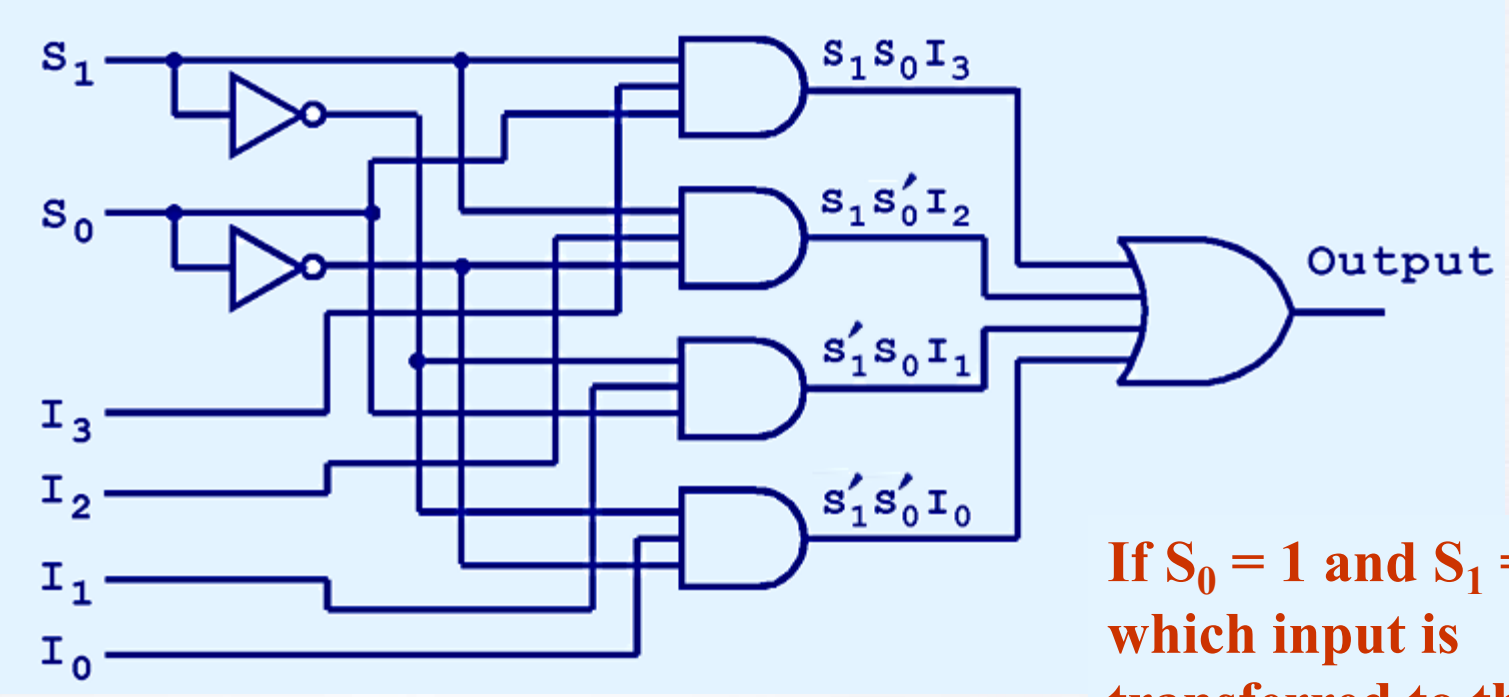

- This is what a 4-to-1 multiplexer looks like on the inside.

If $S_0 = 1$ and $S_1 = 0$, which input is transferred to the output?

© Odua Images/ShutterStock, Inc. Copyright © 2014 by Jones & Bartlett Learning, LLC an Ascend Learning Company
www.jblearning.com

3.5 Combinational Circuits

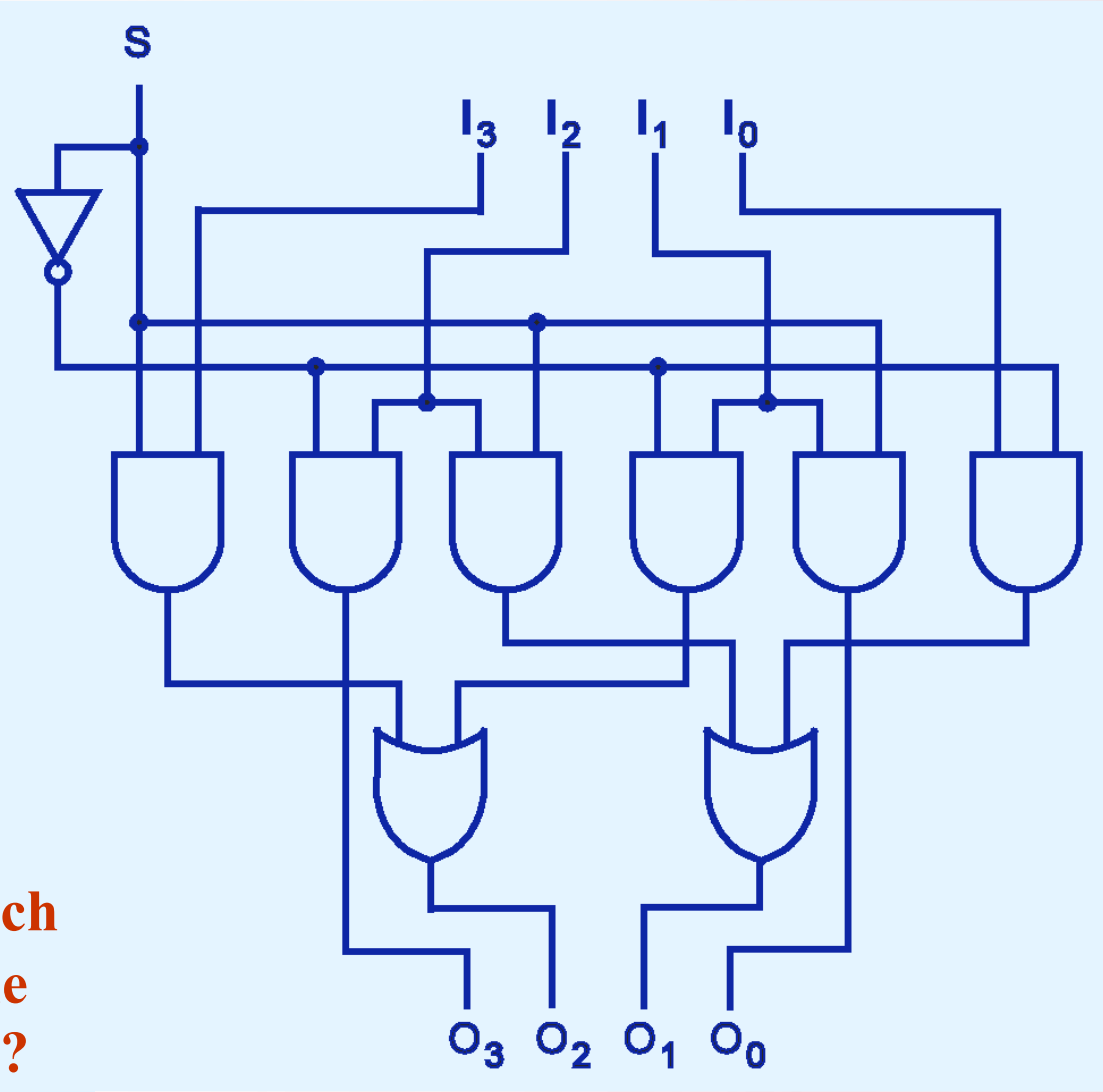

- This shifter moves the bits of a nibble one position to the left or right.

If S = 0, in which direction do the input bits shift?

© Odua Images/ShutterStock, Inc. Copyright © 2014 by Jones & Bartlett Learning, LLC an Ascend Learning Company
www.jblearning.com

3.6 Sequential Circuits

- Combinational logic circuits are perfect for situations when we require the immediate application of a Boolean function to a set of inputs.
- There are other times, however, when we need a circuit to change its value with consideration to its current state as well as its inputs.
  - These circuits have to "remember" their current state.
- *Sequential logic circuits* provide this functionality for us.

© Odua Images/ShutterStock, Inc. Copyright © 2014 by Jones & Bartlett Learning, LLC an Ascend Learning Company
www.jblearning.com

3.6 Sequential Circuits

- As the name implies, sequential logic circuits require a means by which events can be sequenced.
- State changes are controlled by clocks.
  - A "clock" is a special circuit that sends electrical pulses through a circuit.

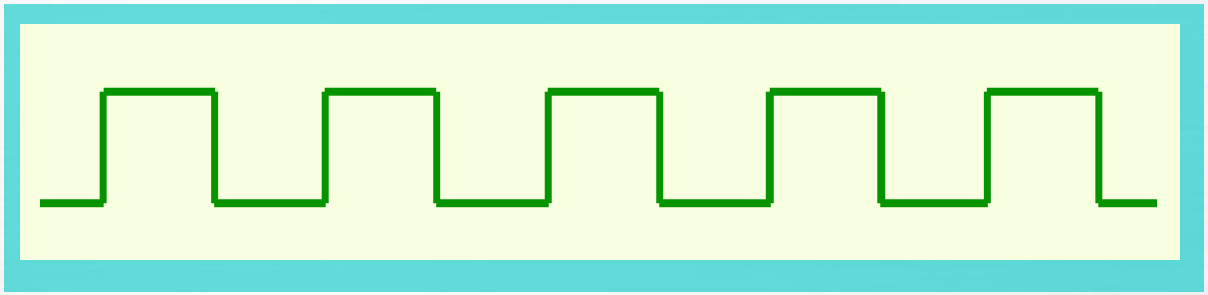

- Clocks produce electrical waveforms such as the one shown below.

© Odua Images/ShutterStock, Inc. Copyright © 2014 by Jones & Bartlett Learning, LLC an Ascend Learning Company
www.jblearning.com

3.6 Sequential Circuits

- State changes occur in sequential circuits only when the clock ticks.

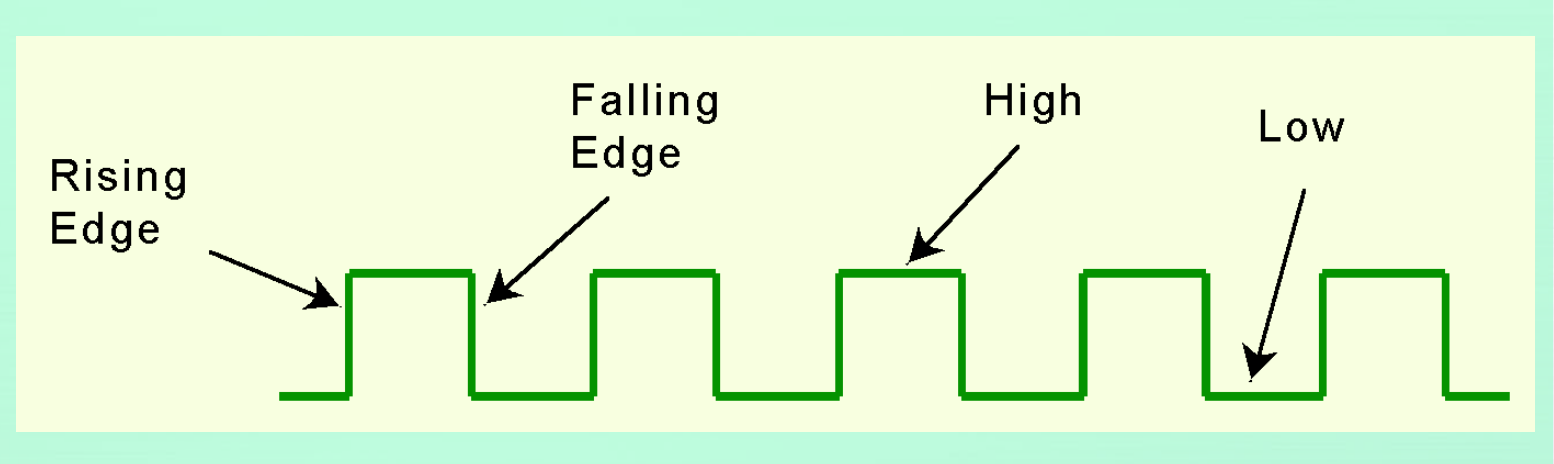

- Circuits can change state on the rising edge, falling edge, or when the clock pulse reaches its highest voltage.

© Odua Images/ShutterStock, Inc. Copyright © 2014 by Jones & Bartlett Learning, LLC an Ascend Learning Company
www.jblearning.com

3.6 Sequential Circuits

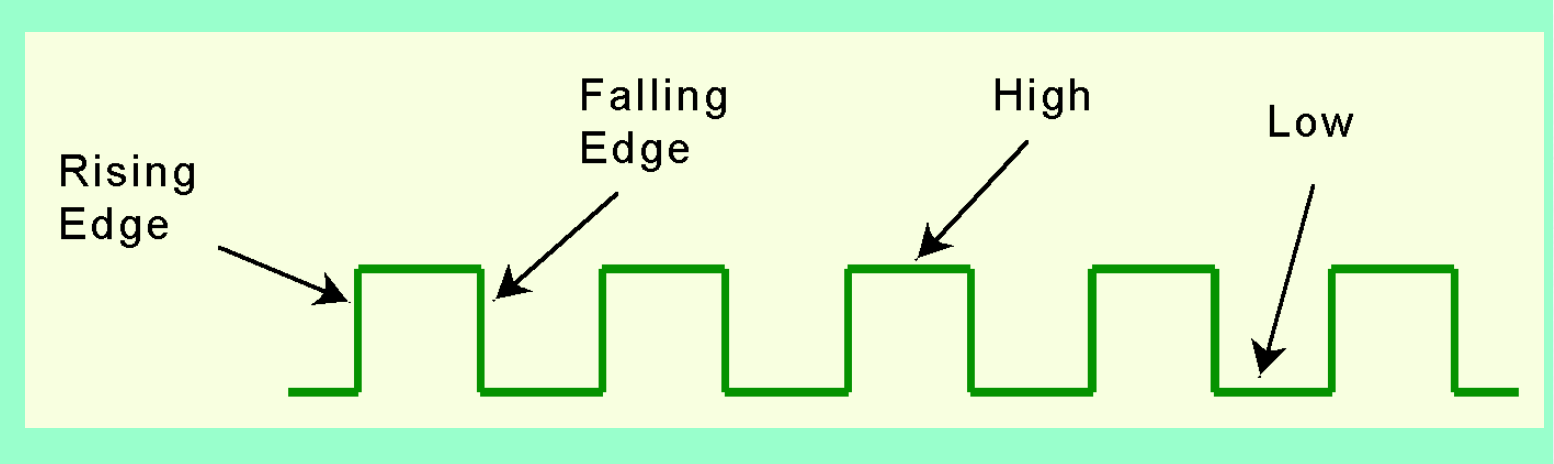

- Circuits that change state on the rising edge, or falling edge of the clock pulse are called *edge-triggered.*
- *Level-triggered circuits* change state when the clock voltage reaches its highest or lowest level.

© Odua Images/ShutterStock, Inc. Copyright © 2014 by Jones & Bartlett Learning, LLC an Ascend Learning Company
www.jblearning.com

3.6 Sequential Circuits

- To retain their state values, sequential circuits rely on *feedback.*
- Feedback in digital circuits occurs when an output is looped back to the input.

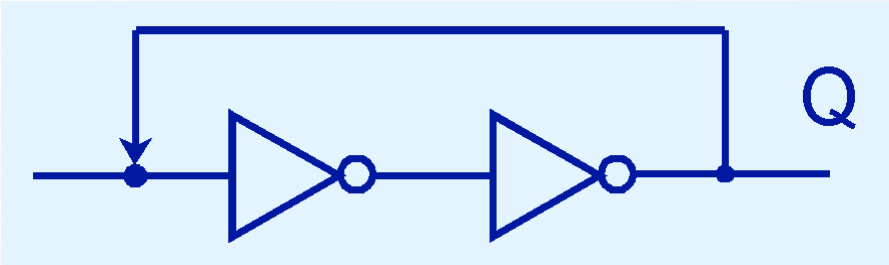

- A simple example of this concept is shown below.
  - If Q is 0 it will always be 0, if it is 1, it will always be 1. Why?

© Odua Images/ShutterStock, Inc. Copyright © 2014 by Jones & Bartlett Learning, LLC an Ascend Learning Company
www.jblearning.com

3.6 Sequential Circuits

- You can see how feedback works by examining the most basic sequential logic components, the SR flip-flop.
  - The "SR" stands for set/reset.

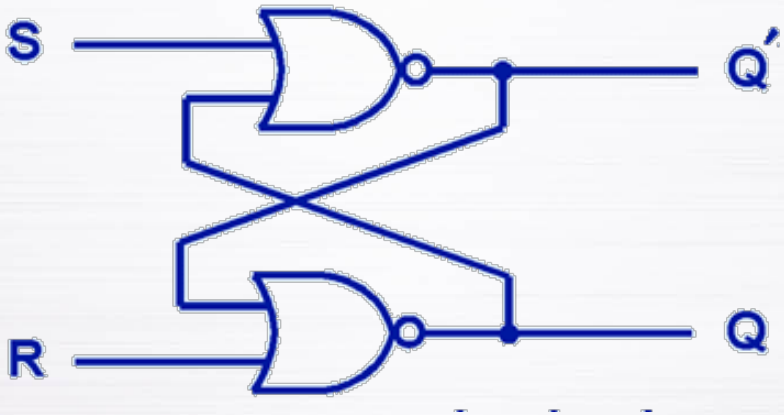

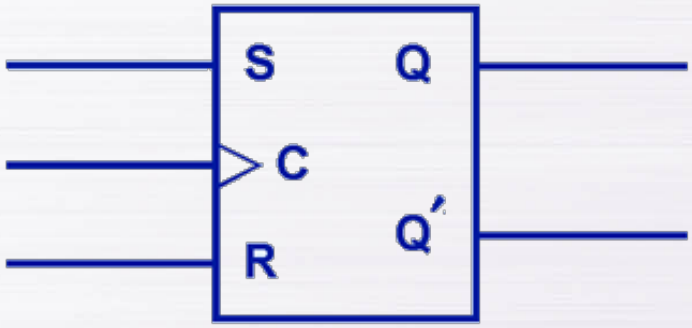

- The internals of an SR flip-flop are shown below, along with its block diagram.

© Odua Images/ShutterStock, Inc. Copyright © 2014 by Jones & Bartlett Learning, LLC an Ascend Learning Company
www.jblearning.com

3.6 Sequential Circuits

- The behavior of an SR flip-flop is described by a characteristic table.

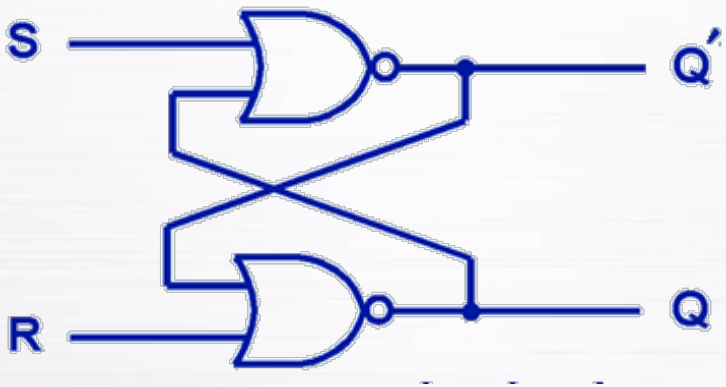

- Q(t) means the value of the output at time t. Q(t+1) is the value of Q after the next clock pulse.

S	R	Q(t+1)
0	0	Q(t) (no change)
0	1	0 (reset to 0)
1	0	1 (set to 1)
1	1	undefined

© Odua Images/ShutterStock, Inc. Copyright © 2014 by Jones & Bartlett Learning, LLC an Ascend Learning Company
www.jblearning.com

3.6 Sequential Circuits

- The SR flip-flop actually has three inputs: S, R, and its current output, Q.
- Thus, we can construct a truth table for this circuit, as shown at the right.
- Notice the two undefined values. When both S and R are 1, the SR flip-flop is unstable.

S	R	Present State Q(t)	Next State Q(t+1)
0	0	0	0
0	0	1	1
0	1	0	0
0	1	1	0
1	0	0	1
1	0	1	1
1	1	0	undefined
1	1	1	undefined

© Odua Images/ShutterStock, Inc. Copyright © 2014 by Jones & Bartlett Learning, LLC an Ascend Learning Company
www.jblearning.com

3.6 Sequential Circuits

- If we can be sure that the inputs to an SR flip-flop will never both be 1, we will never have an unstable circuit. This may not always be the case.
- The SR flip-flop can be modified to provide a stable state when both inputs are 1.

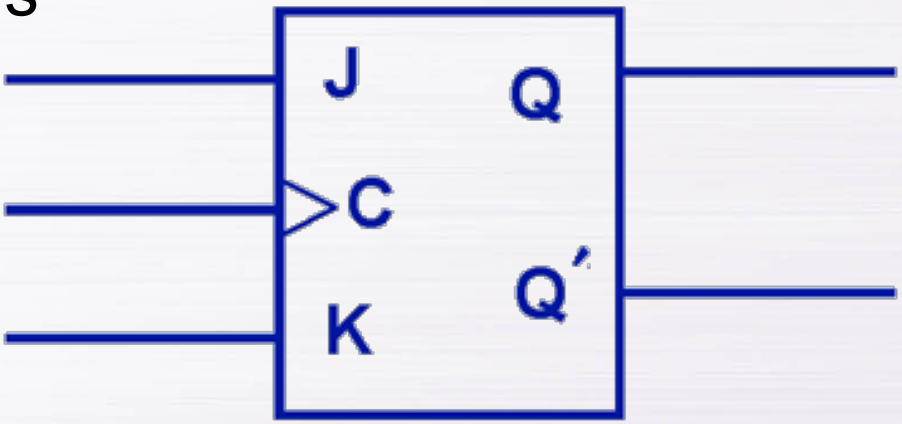

- This modified flip-flop is called a JK flip-flop, shown at the right.

© Odua Images/ShutterStock, Inc. Copyright © 2014 by Jones & Bartlett Learning, LLC an Ascend Learning Company
www.jblearning.com

3.6 Sequential Circuits

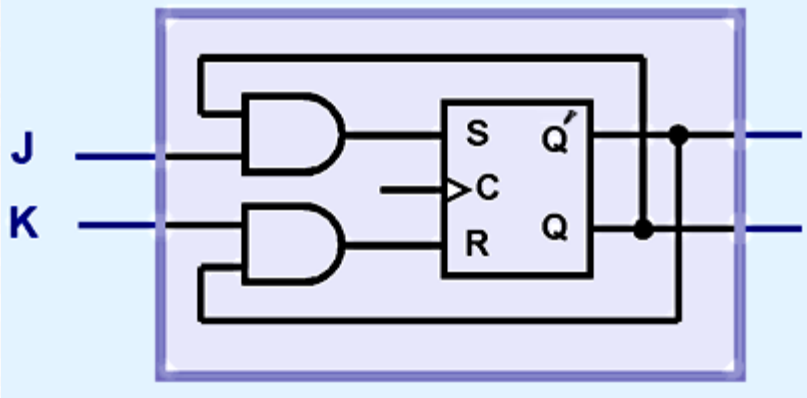

- At the right, we see how an SR flip-flop can be modified to create a JK flip-flop.
- The characteristic table indicates that the flip-flop is stable for all inputs.

J	K	Q(t+1)
0	0	Q(t) (no change)
0	1	0 (reset to 0)
1	0	1 (set to 1)
1	1	Q′(t)

© Odua Images/ShutterStock, Inc. Copyright © 2014 by Jones & Bartlett Learning, LLC an Ascend Learning Company
www.jblearning.com

3.6 Sequential Circuits

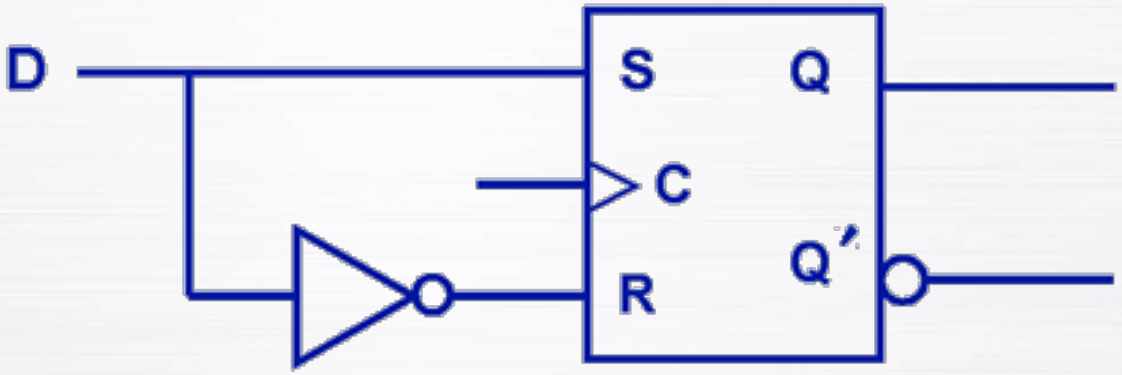

- Another modification of the SR flip-flop is the D flip-flop, shown below with its characteristic table.
- You will notice that the output of the flip-flop remains the same during subsequent clock pulses. The output changes only when the value of D changes.

D	Q(t+1)
0	0
1	1

© Odua Images/ShutterStock, Inc. Copyright © 2014 by Jones & Bartlett Learning, LLC an Ascend Learning Company
www.jblearning.com

3.6 Sequential Circuits

- The D flip-flop is the fundamental circuit of computer memory.

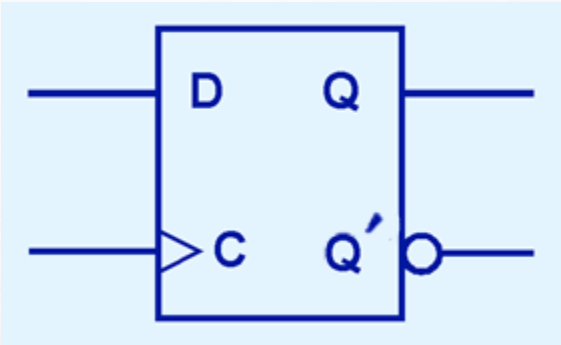

  - D flip-flops are usually illustrated using the block diagram shown below.
- The characteristic table for the D flip-flop is shown at the right.

D	Q(t+1)
0	0
1	1

© Odua Images/ShutterStock, Inc. Copyright © 2014 by Jones & Bartlett Learning, LLC an Ascend Learning Company
www.jblearning.com

3.6 Sequential Circuits

- The behavior of sequential circuits can be expressed using characteristic tables or finite state machines (FSMs).
  - FSMs consist of a set of nodes that hold the states of the machine and a set of arcs that connect the states.
- Moore and Mealy machines are two types of FSMs that are equivalent.
  - They differ only in how they express the outputs of the machine.
- Moore machines place outputs on each node, while Mealy machines present their outputs on the transitions.

© Odua Images/ShutterStock, Inc. Copyright © 2014 by Jones & Bartlett Learning, LLC an Ascend Learning Company
www.jblearning.com

3.6 Sequential Circuits

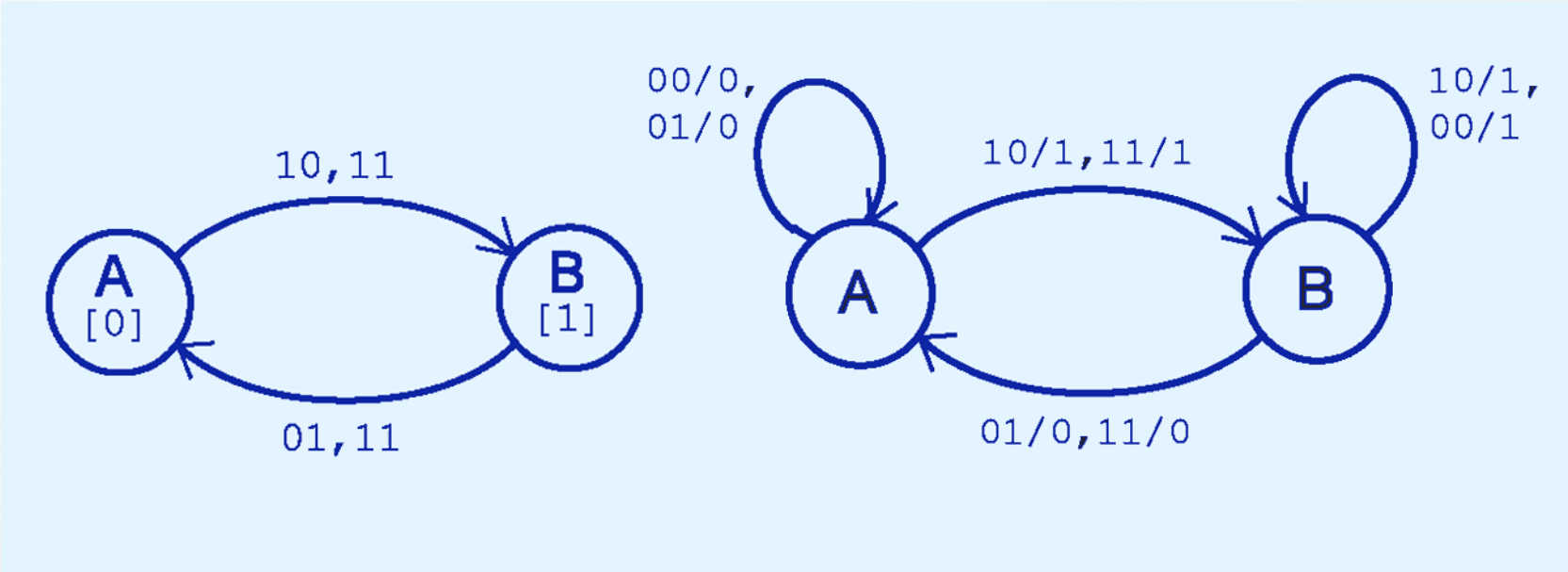

- The behavior of a JK flop-flop is depicted below by a Moore machine (left) and a Mealy machine (right).

© Odua Images/ShutterStock, Inc. Copyright © 2014 by Jones & Bartlett Learning, LLC an Ascend Learning Company
www.jblearning.com

3.6 Sequential Circuits

- Although the behavior of Moore and Mealy machines is identical, their implementations differ.

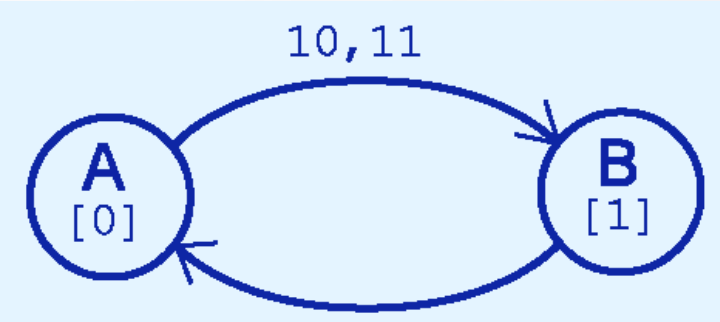

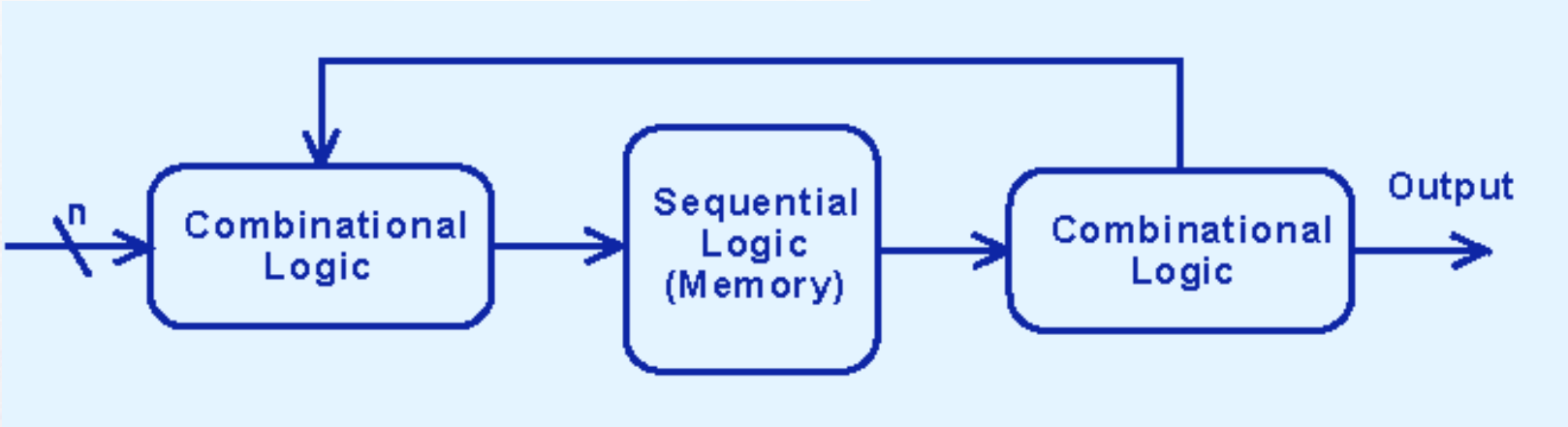

This is our Moore machine.

© Odua Images/ShutterStock, Inc. Copyright © 2014 by Jones & Bartlett Learning, LLC an Ascend Learning Company
www.jblearning.com

3.6 Sequential Circuits

- Although the behavior of Moore and Mealy machines is identical, their implementations differ.

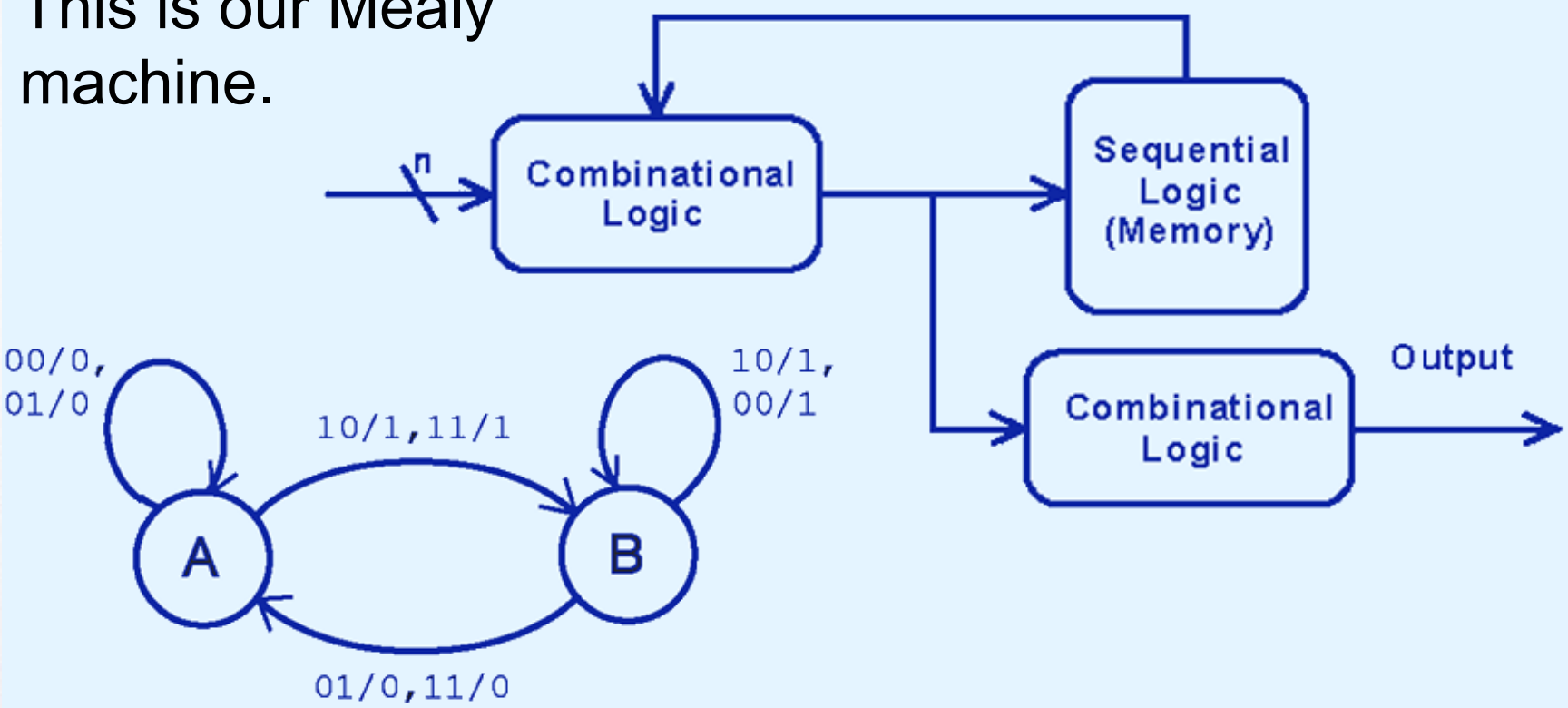

This is our Mealy machine.

© Odua Images/ShutterStock, Inc. Copyright © 2014 by Jones & Bartlett Learning, LLC an Ascend Learning Company
www.jblearning.com

3.6 Sequential Circuits

- It is difficult to express the complexities of actual implementations using only Moore and Mealy machines.
  - For one thing, they do not address the intricacies of timing very well.
  - Secondly, it is often the case that an interaction of numerous signals is required to advance a machine from one state to the next.
- For these reasons, Christopher Clare invented the algorithmic state machine (ASM).

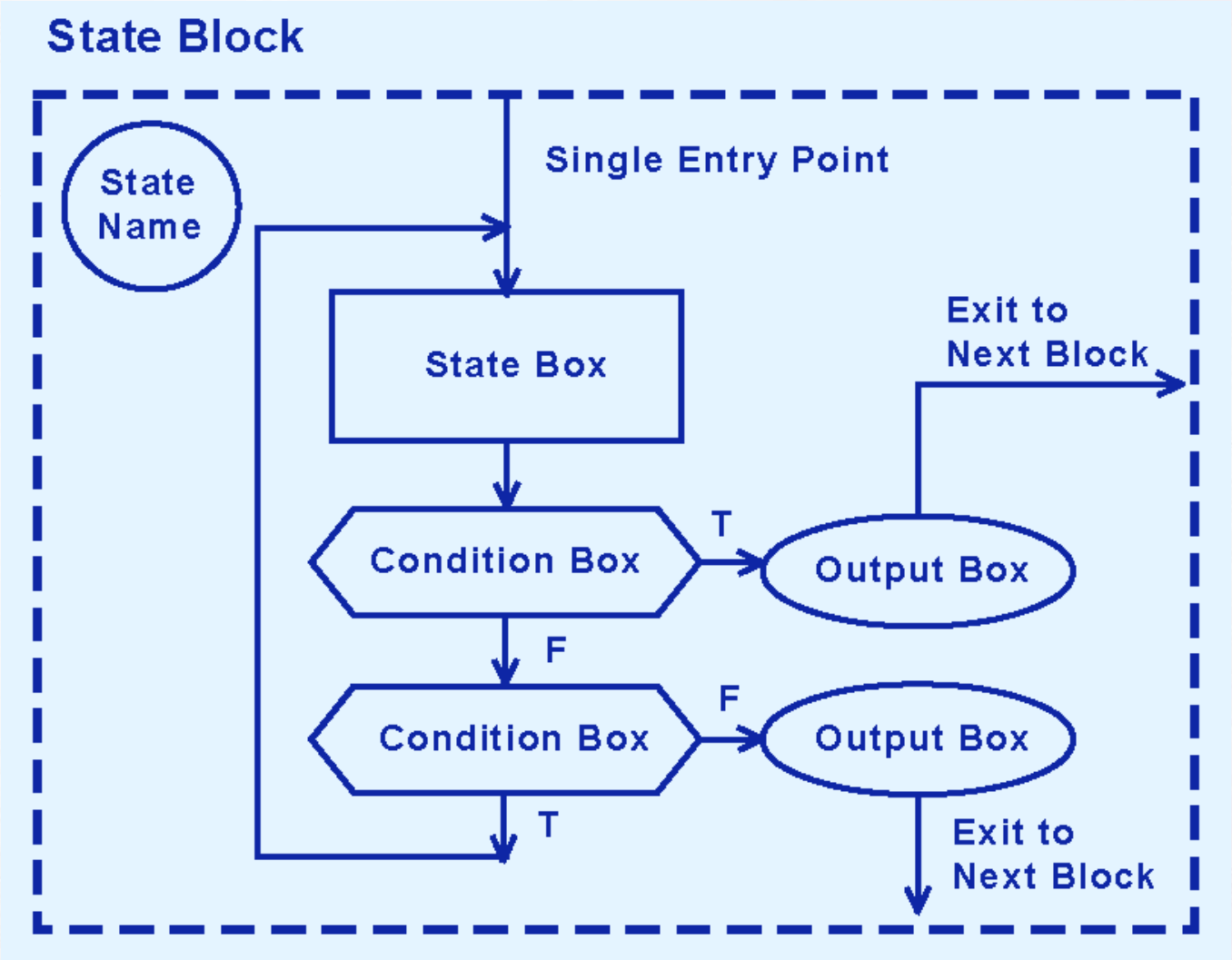

The next slide illustrates the components of an ASM.

© Odua Images/ShutterStock, Inc. Copyright © 2014 by Jones & Bartlett Learning, LLC an Ascend Learning Company
www.jblearning.com

3.6 Sequential Circuits

© Odua Images/ShutterStock, Inc. Copyright © 2014 by Jones & Bartlett Learning, LLC an Ascend Learning Company
www.jblearning.com

3.6 Sequential Circuits

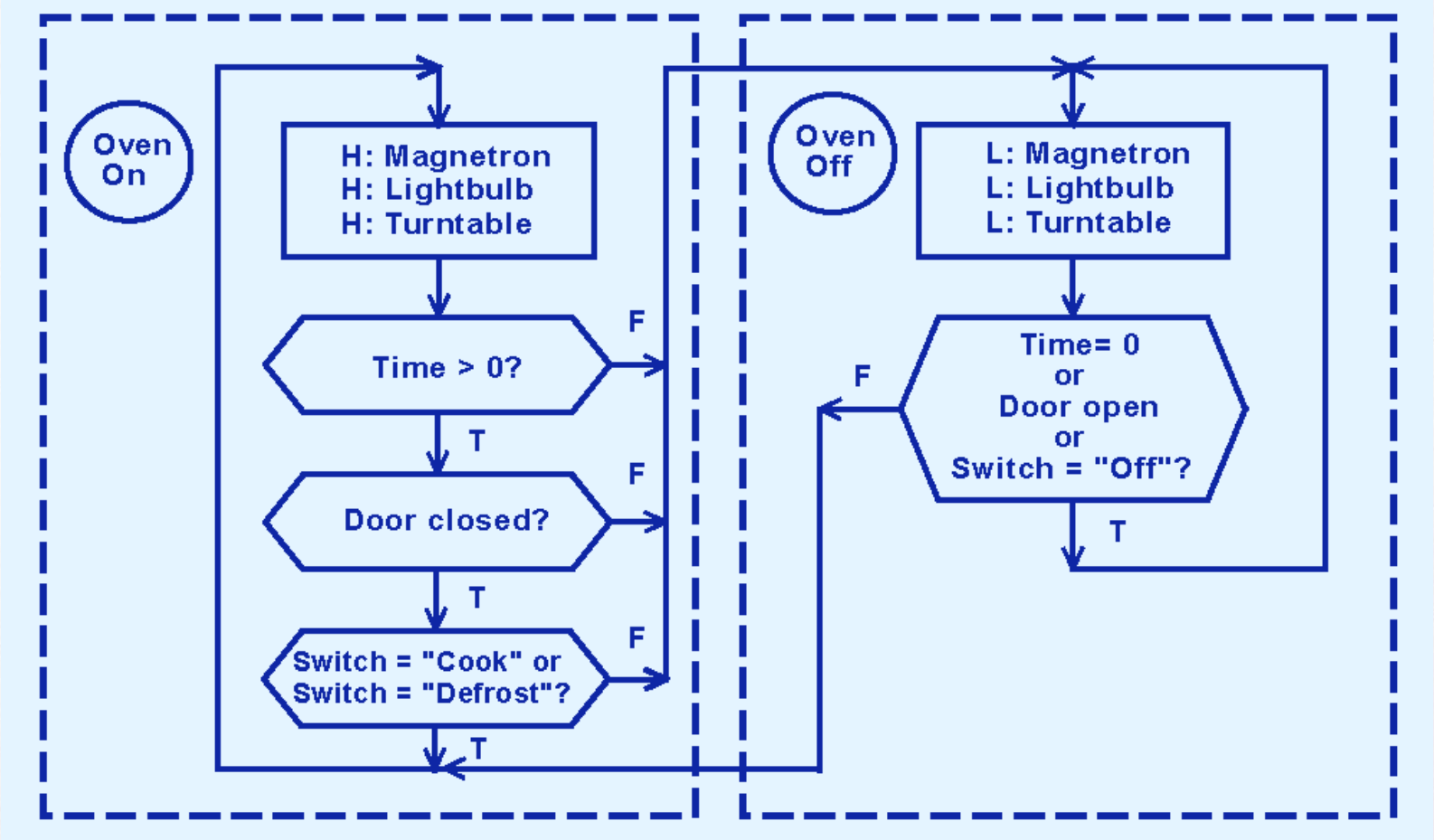

- This is an ASM for a microwave oven.

© Odua Images/ShutterStock, Inc. Copyright © 2014 by Jones & Bartlett Learning, LLC an Ascend Learning Company
www.jblearning.com

3.6 Sequential Circuits

- Sequential circuits are used anytime that we have a “stateful” application.
  - A stateful application is one where the next state of the machine depends on the current state of the machine and the input.
- A stateful application requires both combinational and sequential logic.
- The following slides provide several examples of circuits that fall into this category.

Can you think of others?

© Odua Images/ShutterStock, Inc. Copyright © 2014 by Jones & Bartlett Learning, LLC an Ascend Learning Company
www.jblearning.com

3.6 Sequential Circuits

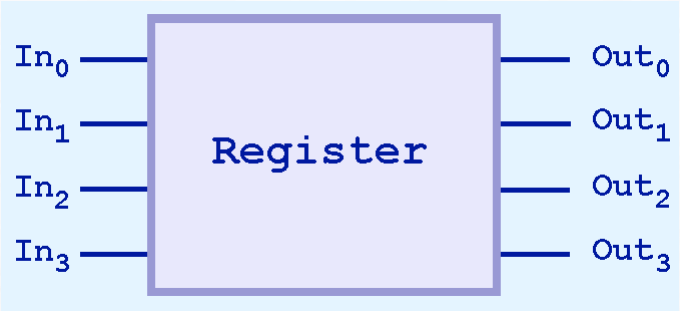

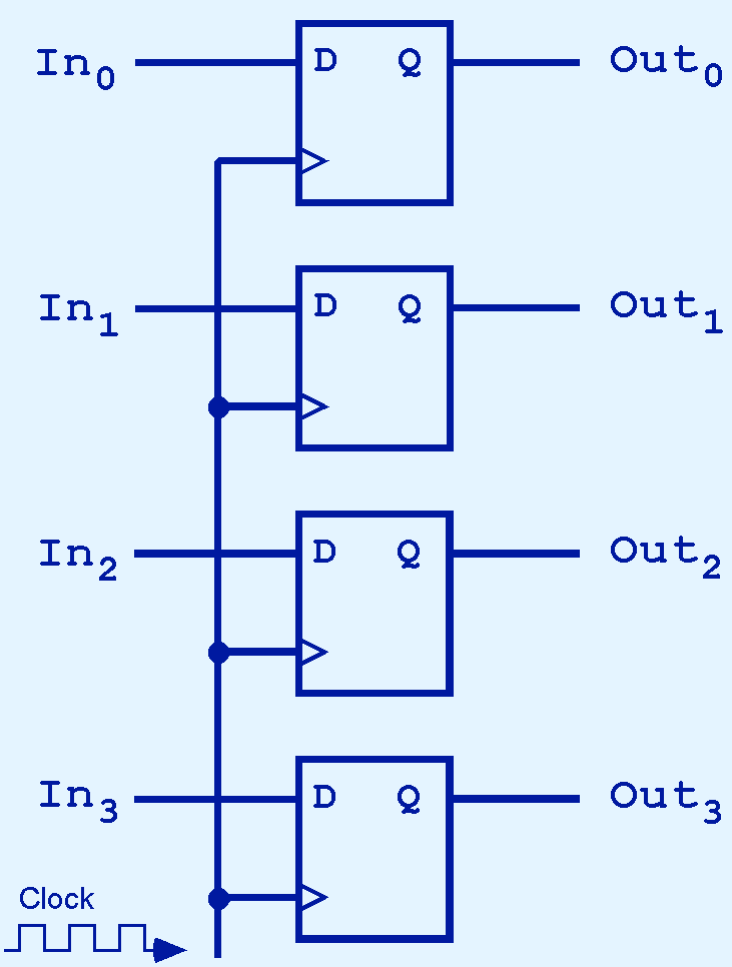

- This illustration shows a 4-bit register consisting of D flip-flops. You will usually see its block diagram (below) instead.

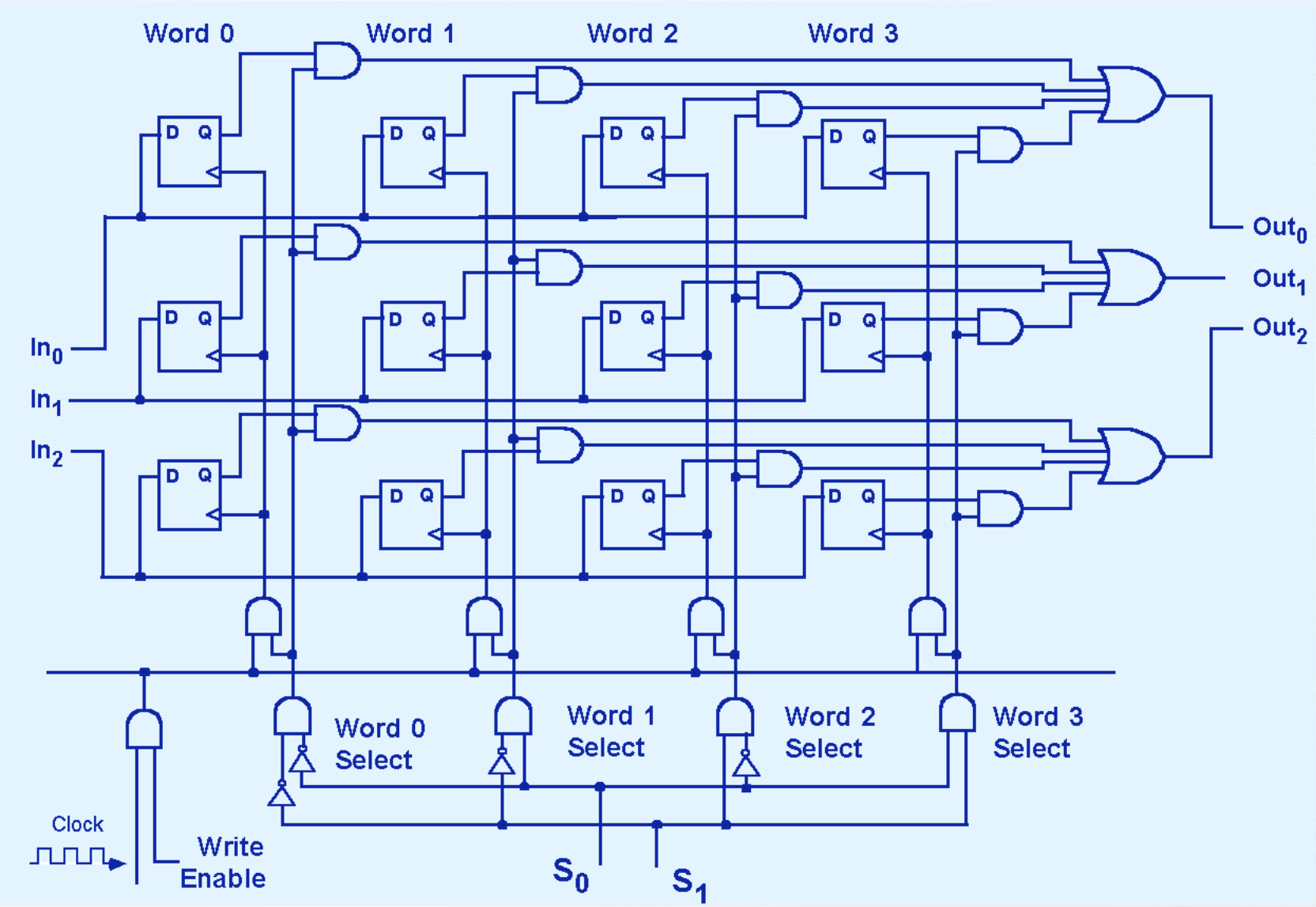

A larger memory configuration is shown on the next slide.

© Odua Images/ShutterStock, Inc. Copyright © 2014 by Jones & Bartlett Learning, LLC an Ascend Learning Company
www.jblearning.com

3.6 Sequential Circuits

© Odua Images/ShutterStock, Inc. Copyright © 2014 by Jones & Bartlett Learning, LLC an Ascend Learning Company
www.jblearning.com

3.6 Sequential Circuits

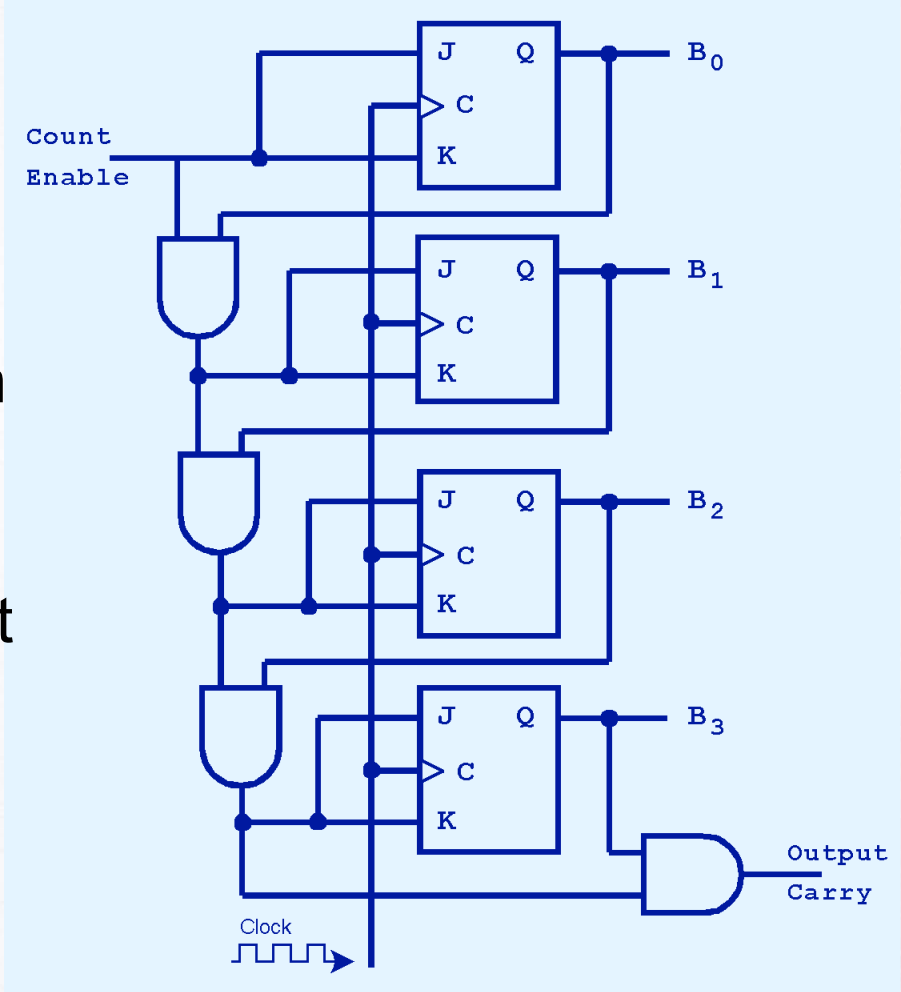

- A binary counter is another example of a sequential circuit.
- The low-order bit is complemented at each clock pulse.
- Whenever it changes from 0 to 1, the next bit is complemented, and so on through the other flip-flops.

© Odua Images/ShutterStock, Inc. Copyright © 2014 by Jones & Bartlett Learning, LLC an Ascend Learning Company
www.jblearning.com

3.6 Sequential Circuits

- Convolutional coding and decoding requires sequential circuits.
- One important convolutional code is the (2,1) convolutional code that underlies the PRML code that is briefly described at the end of Chapter 2.
- A (2, 1) convolutional code is so named because two symbols are output for every one symbol input.
- A convolutional encoder for PRML with its characteristic table is shown on the next slide.

© Odua Images/ShutterStock, Inc. Copyright © 2014 by Jones & Bartlett Learning, LLC an Ascend Learning Company
www.jblearning.com

3.6 Sequential Circuits

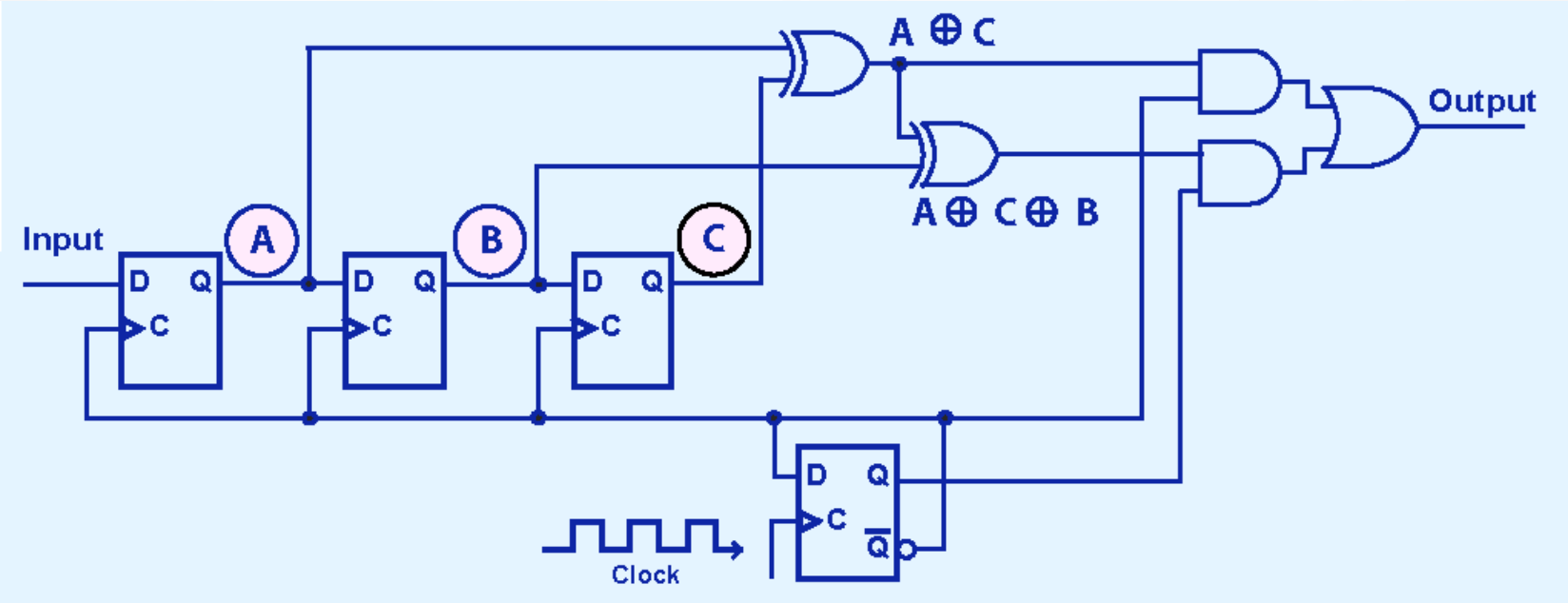

Input A	Current State B C	Next State B C	Output
0	00	00	00
1	00	10	11
0	01	00	11
1	01	10	00

Input A	Current State B C	Next State B C	Output
0	10	01	10
1	10	11	01
0	11	01	01
1	11	11	10

© Odua Images/ShutterStock, Inc. Copyright © 2014 by Jones & Bartlett Learning, LLC an Ascend Learning Company
www.jblearning.com

3.6 Sequential Circuits

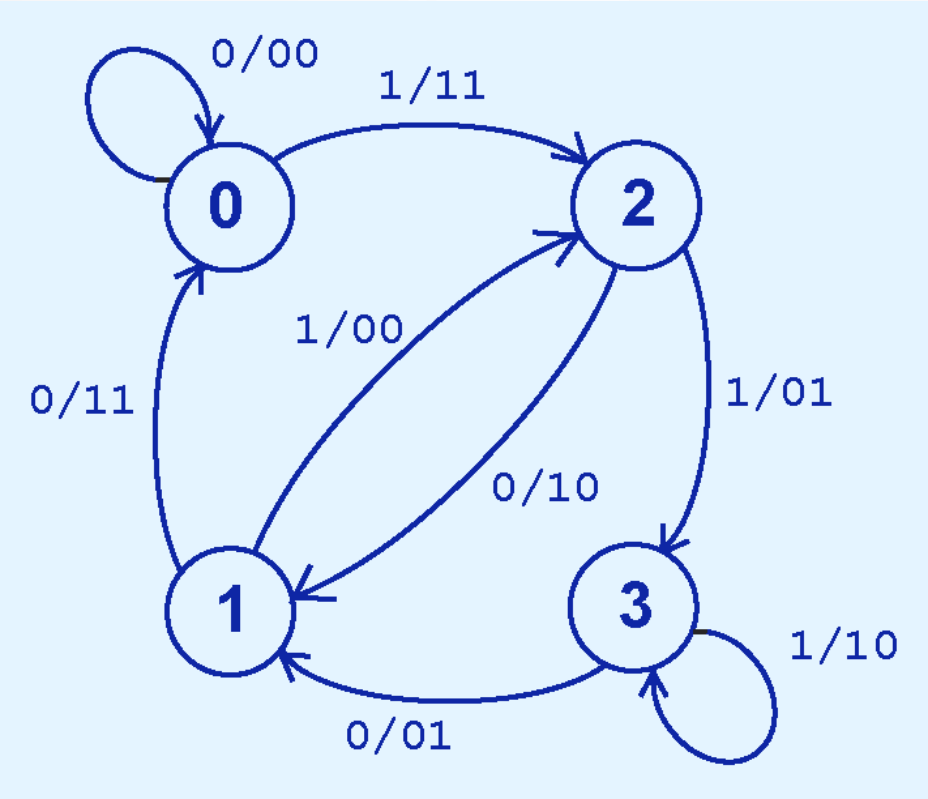

This is the Mealy machine for our encoder.

Input A	Current State B C	Next State B C	Output
0	00	00	00
1	00	10	11
0	01	00	11
1	01	10	00
0	10	01	10
1	10	11	01
0	11	01	01
1	11	11	10

© Odua Images/ShutterStock, Inc. Copyright © 2014 by Jones & Bartlett Learning, LLC an Ascend Learning Company
www.jblearning.com

3.6 Sequential Circuits

- The fact that there is a limited set of possible state transitions in the encoding process is crucial to the error correcting capabilities of PRML.

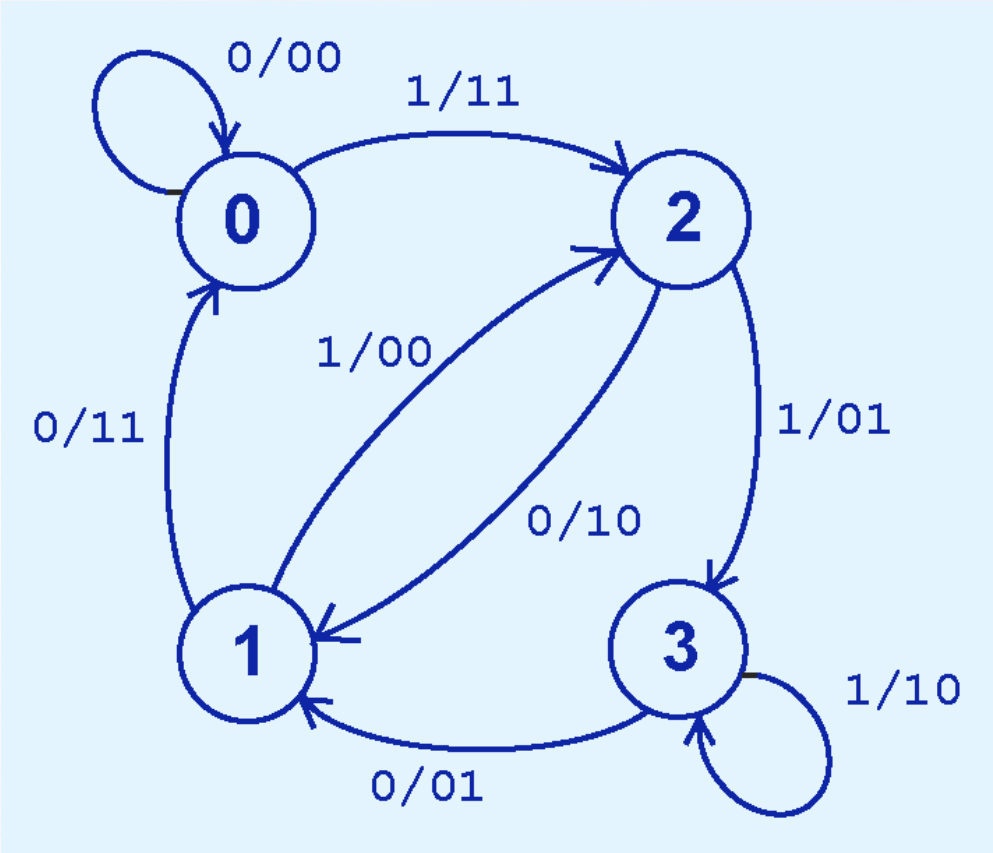

- You can see by our Mealy machine for encoding that:

F(1101 0010) = 11 01 01 00 10 11 11 10.

© Odua Images/ShutterStock, Inc. Copyright © 2014 by Jones & Bartlett Learning, LLC an Ascend Learning Company
www.jblearning.com

3.6 Sequential Circuits

- The decoding of our code is provided by inverting the inputs and outputs of the Mealy machine for the encoding process.

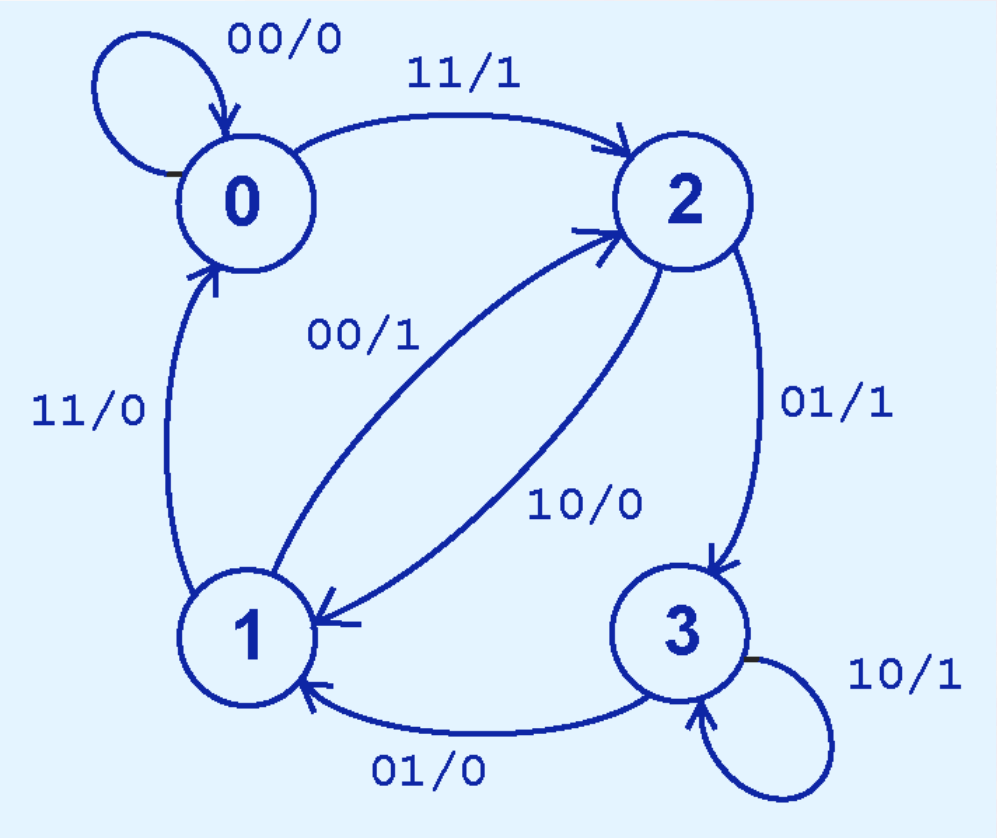

- You can see by our Mealy machine for decoding that:

F(11 01 01 00 10 11 11 10) = 1101 0010

© Odua Images/ShutterStock, Inc. Copyright © 2014 by Jones & Bartlett Learning, LLC an Ascend Learning Company
www.jblearning.com

3.6 Sequential Circuits

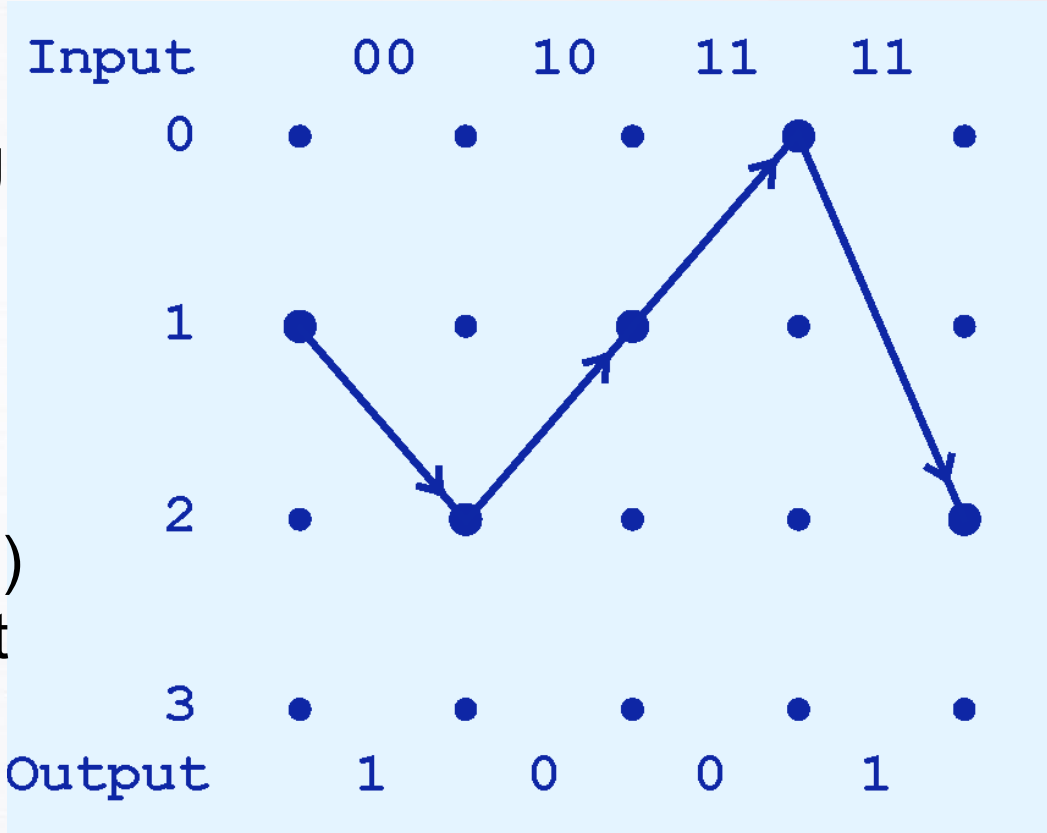

- Yet another way of looking at the decoding process is through a lattice diagram.
- Here we have plotted the state transitions based on the input (top) and showing the output at the bottom for the string 00 10 11 11.

F(00 10 11 11) = 1001

© Odua Images/ShutterStock, Inc. Copyright © 2014 by Jones & Bartlett Learning, LLC an Ascend Learning Company
www.jblearning.com

3.6 Sequential Circuits

- Suppose we receive the erroneous string: 10 10 11 11.

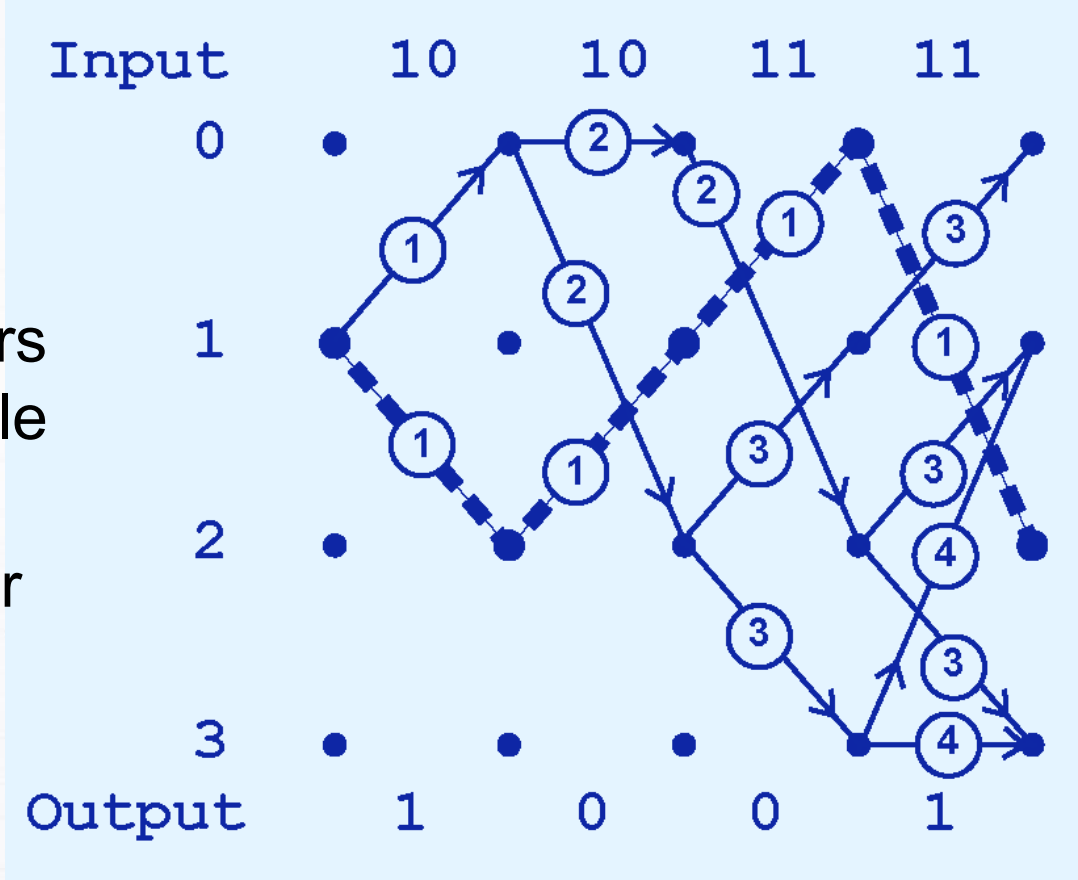

- Here we have plotted the accumulated errors based on the allowable transitions.
- The path of least error outputs 1001, thus 1001 is the string of maximum likelihood.

F(00 10 11 11) = 1001

© Odua Images/ShutterStock, Inc. Copyright © 2014 by Jones & Bartlett Learning, LLC an Ascend Learning Company
www.jblearning.com

3.7 Designing Circuits

- We have seen digital circuits from two points of view: digital analysis and digital synthesis.
  - *Digital analysis* explores the relationship between a circuits inputs and its outputs.
  - *Digital synthesis* creates logic diagrams using the values specified in a truth table.
- Digital systems designers must also be mindful of the physical behaviors of circuits to include minute propagation delays that occur between the time when a circuit's inputs are energized and when the output is accurate and stable.

© Odua Images/ShutterStock, Inc. Copyright © 2014 by Jones & Bartlett Learning, LLC an Ascend Learning Company
www.jblearning.com

3.7 Designing Circuits

- Digital designers rely on specialized software to create efficient circuits.
  - Thus, software is an enabler for the construction of better hardware.
- Of course, software is in reality a collection of algorithms that could just as well be implemented in hardware.
  - Recall the Principle of Equivalence of Hardware and Software.

© Odua Images/ShutterStock, Inc. Copyright © 2014 by Jones & Bartlett Learning, LLC an Ascend Learning Company
www.jblearning.com

3.7 Designing Circuits

- When we need to implement a simple, specialized algorithm and its execution speed must be as fast as possible, a hardware solution is often preferred.
- This is the idea behind *embedded systems*, which are small special-purpose computers that we find in many everyday things.
- Embedded systems require special programming that demands an understanding of the operation of digital circuits, the basics of which you have learned in this chapter.

© Odua Images/ShutterStock, Inc. Copyright © 2014 by Jones & Bartlett Learning, LLC an Ascend Learning Company
www.jblearning.com

Chapter 3 Conclusion

- Computers are implementations of Boolean logic.
- Boolean functions are completely described by truth tables.
- Logic gates are small circuits that implement Boolean operators.
- The basic gates are AND, OR, and NOT.
  - The XOR gate is very useful in parity checkers and adders.
- The “universal gates” are NOR, and NAND.

© Odua Images/ShutterStock, Inc. Copyright © 2014 by Jones & Bartlett Learning, LLC an Ascend Learning Company
www.jblearning.com

Chapter 3 Conclusion

- Computer circuits consist of combinational logic circuits and sequential logic circuits.
- Combinational circuits produce outputs (almost) immediately when their inputs change.
- Sequential circuits require clocks to control their changes of state.
- The basic sequential circuit unit is the flip-flop: The behaviors of the SR, JK, and D flip-flops are the most important to know.

© Odua Images/ShutterStock, Inc. Copyright © 2014 by Jones & Bartlett Learning, LLC an Ascend Learning Company
www.jblearning.com

Chapter 3 Conclusion

- The behavior of sequential circuits can be expressed using characteristic tables or through various finite state machines.
- Moore and Mealy machines are two finite state machines that model high-level circuit behavior.
- Algorithmic state machines are better than Moore and Mealy machines at expressing timing and complex signal interactions.
- Examples of sequential circuits include memory, counters, and Viterbi encoders and decoders.

© Odua Images/ShutterStock, Inc. Copyright © 2014 by Jones & Bartlett Learning, LLC an Ascend Learning Company
www.jblearning.com

End of Chapter 3

© Odua Images/ShutterStock, Inc. Copyright © 2014 by Jones & Bartlett Learning, LLC an Ascend Learning Company
www.jblearning.com