CS 168 Routing I
Summer 2025 Discussion 3

1 Distance Vector

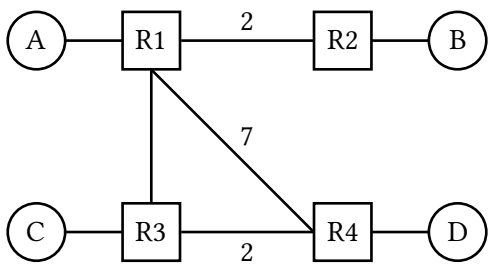

Consider running the distance-vector protocol on the topology below. Unlabeled links have cost 1.

The routing tables start out initially with direct routes only:

R1's table

Dest.	Hop, Dist.
A	Direct, 1

R2's table

Dest.	Hop, Dist.
B	Direct, 1

R3's table

Dest.	Hop, Dist.
C	Direct, 1

R4's table

Dest.	Hop, Dist.
D	Direct, 1

Assumptions for this question:

- Each subpart continues on from the previous subparts. After finishing each subpart, we suggest first copying your answer to the next subpart before solving the next subpart.
- No other events occur other than the ones specified.
- We use triggered updates: a router sends out advertisements immediately after its table updates.
- We do not use incremental updates: when a router sends out advertisements, it advertises all entries in its table.
- You may not need to fill in all the rows.

1.1 EVENT: **R3 advertises its routes to R1 and R4.**

What do the routing tables look like after receiving R3's routes?

R1's table

Dest.	Hop, Dist.
A	Direct, 1

R2's table

Dest.	Hop, Dist.
B	Direct, 1

R3's table

Dest.	Hop, Dist.
C	Direct, 1

R4's table

Dest.	Hop, Dist.
D	Direct, 1

1.2 Which routers will advertise their routes after receiving R3′s routes?

1.3 EVENT: **R1 advertises its routes to R2, R3, and R4.**

What do the routing tables look like after receiving R1′s routes?

R1′s table

Dest.	**Hop, Dist.**
A	Direct, 1

R2′s table

Dest.	**Hop, Dist.**
B	Direct, 1

R3′s table

Dest.	**Hop, Dist.**
C	Direct, 1

R4′s table

Dest.	**Hop, Dist.**
D	Direct, 1

1.4 EVENT: **R4 advertises its routes to R1 and R3.**

What do the routing tables look like after receiving R4′s routes?

R1′s table

Dest.	**Hop, Dist.**
A	Direct, 1

R2′s table

Dest.	**Hop, Dist.**
B	Direct, 1

R3′s table

Dest.	**Hop, Dist.**
C	Direct, 1

R4′s table

Dest.	**Hop, Dist.**
D	Direct, 1

1.5 EVENT: **R1 advertises its routes to R2, R3, and R4.**

What do the routing tables look like after receiving R1′s routes?

R1′s table

Dest.	**Hop, Dist.**
A	Direct, 1

R2′s table

Dest.	**Hop, Dist.**
B	Direct, 1

R3′s table

Dest.	**Hop, Dist.**
C	Direct, 1

R4′s table

Dest.	**Hop, Dist.**
D	Direct, 1

Dest.	Hop, Dist.	Dest.	Hop, Dist.	Dest.	Hop, Dist.	Dest.	Hop, Dist.

1.6 At this point, what path does R2 use to reach D, and what is the cost?

1.7 EVENT: **R3 advertises its routes to R1 and R4.**

What do the routing tables look like now?

R1′s table

Dest.	Hop, Dist.
A	Direct, 1

R2′s table

Dest.	Hop, Dist.
B	Direct, 1

R3′s table

Dest.	Hop, Dist.
C	Direct, 1

R4′s table

Dest.	Hop, Dist.
D	Direct, 1

1.8 Let us now reflect on the routing state after all the advertisements in the previous subparts. In theory, under the most optimal routing state that's attainable, what is the least-cost path that R2 could use to reach D? Do the current routing tables reflect this? If not, what additional advertisement(s) could be done to allow R2 to reach D optimally? If such additional advertisement(s) must be done, express them in this form: `Router X advertises its routes to Router Y`,

2 Split Horizon and Poison

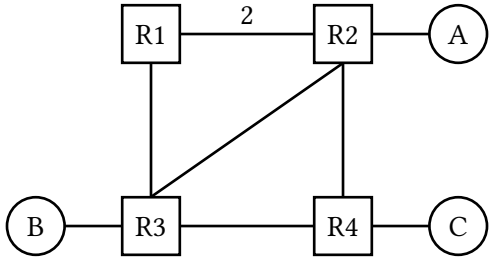

All **unlabeled** links have a cost of 1. The parts of the question do **not** build on each other.

2.1 Assume that the routers use **split horizon**. Say that R4 advertises (A: 2, C : 1) to R3. Assuming that R3 has received no other advertisements, what does R3 now tell R4 about R3′s path to A?

2.2 Assume that the routers use **poisoned reverse**. Routing tables have not converged and R3 believes its shortest path to A is through R1 (this path is R3-R1-R2 of length 4). R3 advertises its routes to R4. Now, R4 advertises to R3. R4 bases this advertisement off of its routing table which has: (B: 2, A: 2, C : 1). After recomputing its routes, R3 advertises its routes to R4. What is the advertised distance to A?

2.3 Consider the simple topology (A-R1-R2-R3). Assume that routing tables have converged, with R1 believing its shortest path to A is through R2 (this path is R1-R2-A of length 3). Then, suppose that link R1-R2 goes down. When R1 advertises to R3 (A: ∞), is this an act of **poisoning a route** or **poisoned reverse**?

2.4 **Poisoning a route** and **poisoned reverse** might sound similar, but actually we can think of one of them as being "honest" while the other one is "lying." Which one tells the truth, and which one tells a white lie to keep the network functioning?

3 Count to Infinity

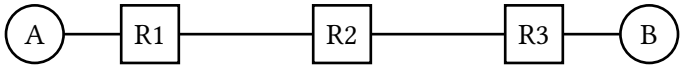

For part 1 of this question there is no split-horizon or poisoned reverse, and advertisements are only sent periodically (aka when it is explicitly stated).

3.1 What do the routing tables look like once R1, R2 and R3 converge?

R1′s table

Dest.	**Hop, Dist.**
A	Direct, 1

R2′s table

Dest.	**Hop, Dist.**

R3′s table

Dest.	**Hop, Dist.**
B	Direct, 1

3.2 What periodic advertisement will R1 and R2 send to each other? (One such message is given as an example)

From	**To**	**(Destination, Distance)**
R1	R2	(A, 1)

3.3 **EVENT**: **The link between R2 and R3 goes down.**

What will R1 and R2 send to each other?

From	**To**	**(Destination, Distance)**

3.4 **EVENT**: R2′s route to B **finally** expires.

After R1 and R2 exchange advertisements again, what will their routing tables look like?

R1′s table R2′s table R3′s table

Dest.	Hop, Dist.
A	Direct, 1

Dest.	Hop, Dist.

Dest.	Hop, Dist.
B	Direct, 1
A	R2, 3

3.5 **EVENT**: R1′s route to B expires.

After R1 and R2 exchange advertisements again, what will their routing tables look like?

R1′s table

Dest.	Hop, Dist.
A	Direct, 1

R2′s table

Dest.	Hop, Dist.

R3′s table

Dest.	Hop, Dist.
B	Direct, 1
A	R2, 3

3.6 Is this good?

For the remainder of this question, there is **split-horizon**, but **no** poisoned reverse, and advertisements are only sent periodically (i.e., when it is explicitly stated). Also, all dropped links are back up, and the routing state starts out converged!

3.7 What will R1 and R2 send to each other after everything has converged?

From	To	(Destination, Distance)

3.8 **EVENT**: The link between R2 and R3 goes down.

What will R1 and R2 send to each other?

From	To	(Destination, Distance)

3.9 **EVENT**: R2′s route to B **finally** expires.

After R1 and R2 exchange advertisements again, what will their routing tables look like?

R1′s table

Dest.	**Hop, Dist.**
A	Direct, 1

R2′s table

Dest.	**Hop, Dist.**

R3′s table

Dest.	**Hop, Dist.**
B	Direct, 1
A	R2, 3

3.10 Will this end well?