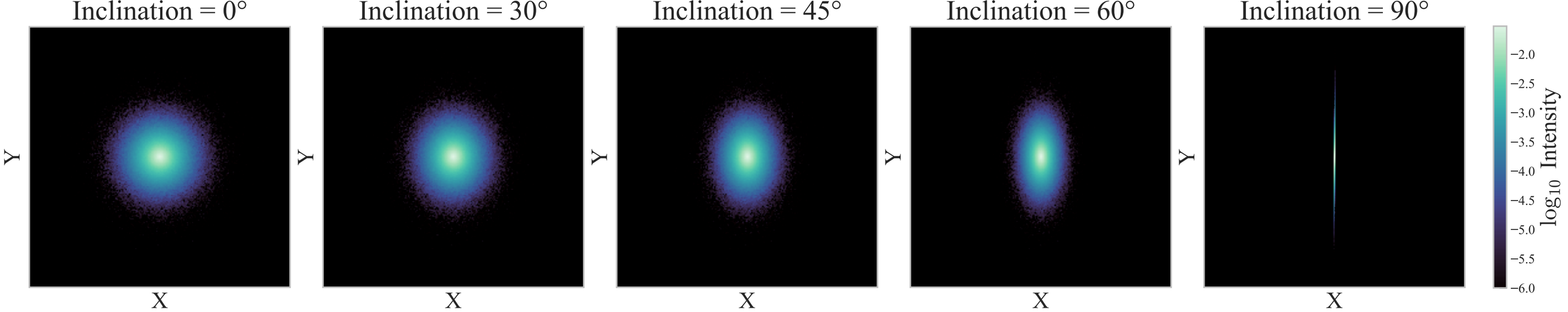
Inclination = 0°
Inclination = 30°
Inclination = 45°
Inclination = 60°
Inclination = 90°
Y
X
−2.0
−2.5
−3.0
−3.5
−4.0
−4.5
−5.0
−5.5
−6.0
$\log_{10}$ Intensity