OIR TEST SOLVED QUESTION PAPERS - SET -1

1.

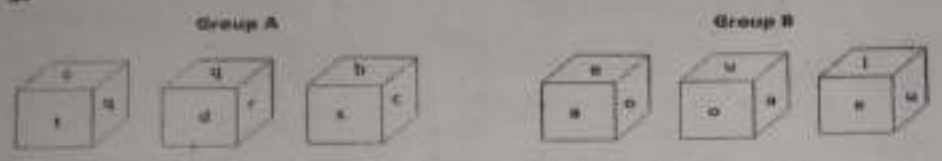

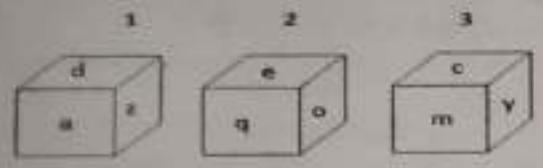

Which one of the following cubes can possibly belong to Group A?

2. Write the number of the choice that applies best to the statement given below:
A boy is sitting on the backseat of the car. When the driver of the car starts it suddenly, the boy bends towards the backside.

(1) True (2) Probable (3) False (4) Absurd

3.

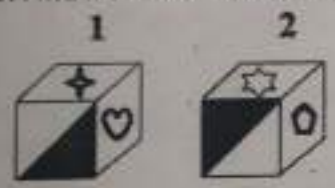

Find if the two cubes are alike. Write 'Yes' or 'No' on the answer sheet:

4.

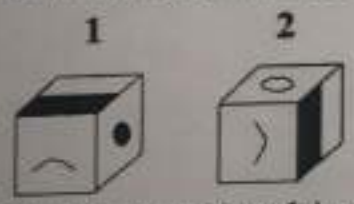

Find if the two cubes are alike. Write 'Yes' or 'No' on the answer sheet:

5.

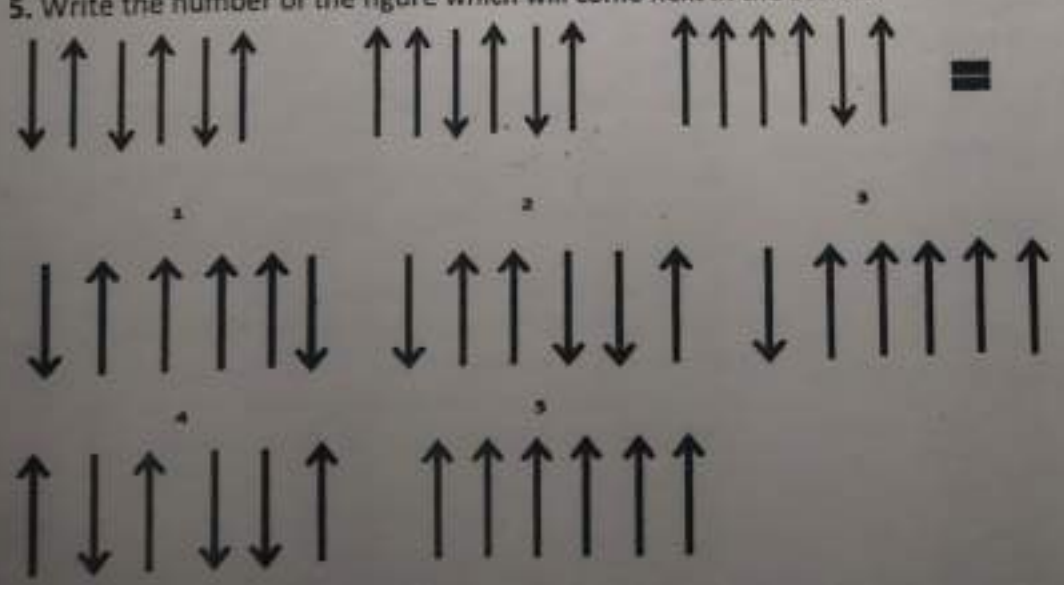

Write the number of the figure which will come next in the series:

6.

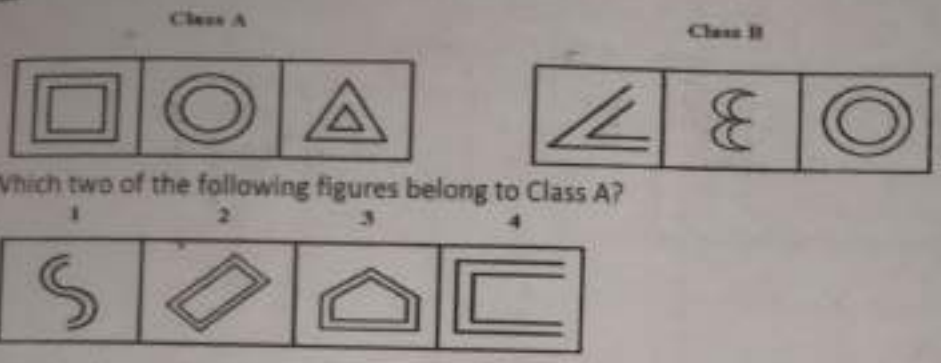

7.

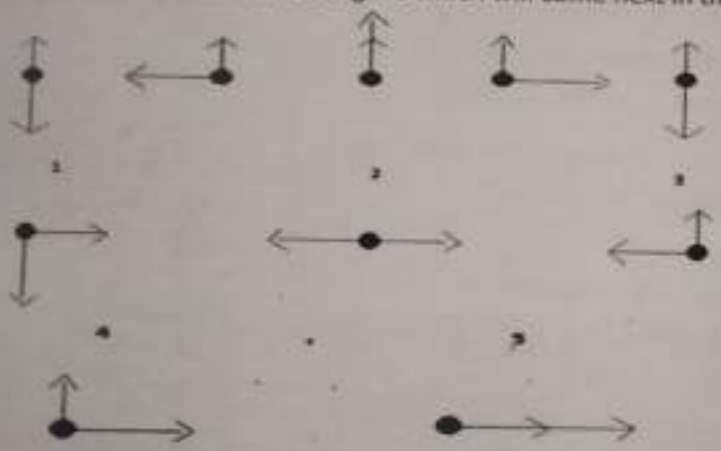

Write the number of the figure which will come next in the series:

8.

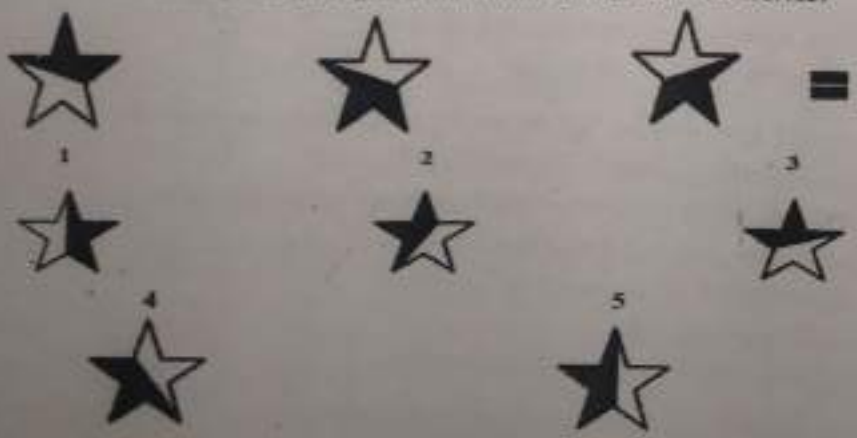

Write the number of the figure which will come next in the series:

9. Write the last letter of the rearranged sentence.

not that gold glitters is all

10. Write the SECOND letter of the rearranged word.

LESINANCSEL is next to godliness.

11. Animal is to Meat as Mine is to _____

(1) Cloth (2) Paper (3) Mineral (4) Fabric (5) Memory

12.

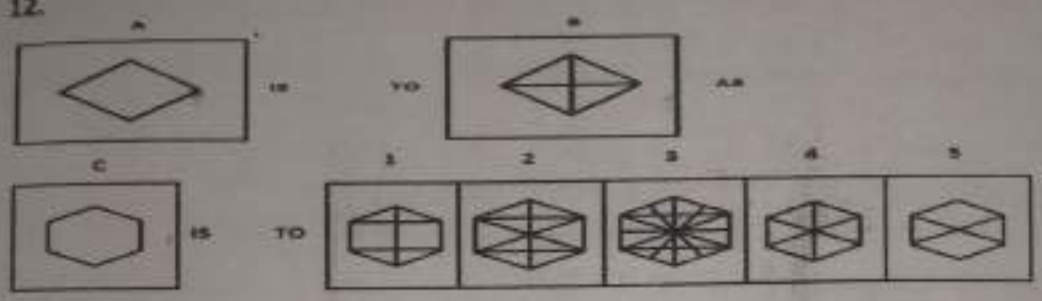

13. Which two sets of letters will come next in the following series?
ZXW, VTS, RPO, NLK, _____, _____.

14.

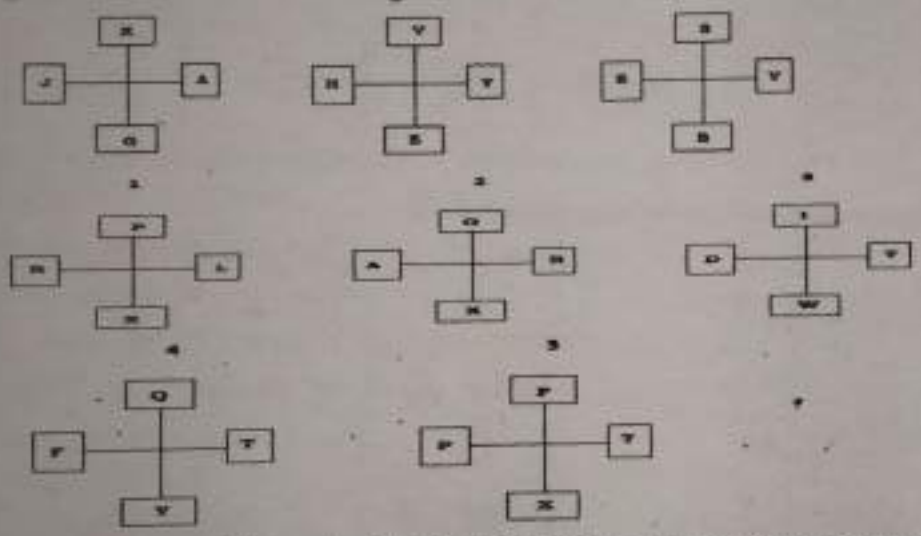

Write the number of the figure which will come next in the series:

15. Which item will stand middle if the following are rearranged proper order?
(1) College (2) Marriage (3) Kindergarten (4) Profession (5) School

16. Which word does not belong to the same class as others?
(1) Deer (2) Kangaroo (3) Zebra (4) Hyena (5) Giraffe

17.

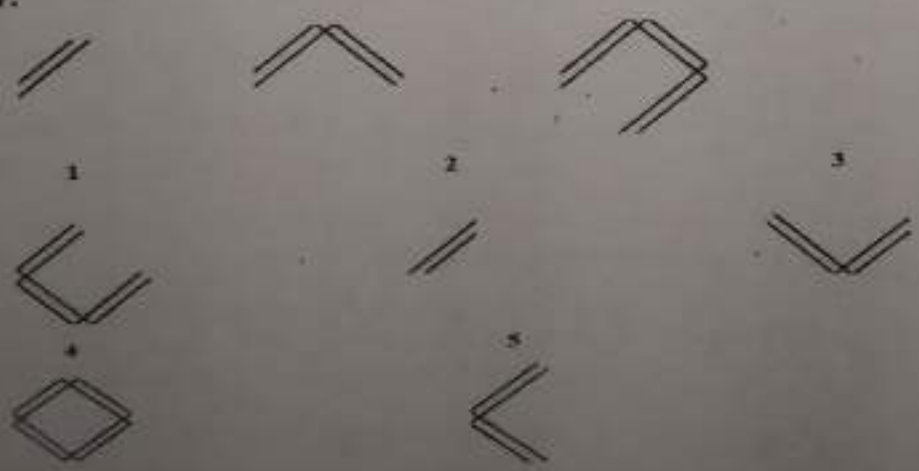

18. Choose one word from each of the following three lines to make a correct, true and meaningful sentence.

If you [(1) sing	(2) hear	(3) speak	(4) dance]
[(1) loud	(2) mild	(3) melody	(4) jazz] music,
It will [(1) impede	(2) impair	(3) impose	(4) impel] your hearing

19. Write the number which will come LAST in the dictionary?

(1) Sports (2) Sparrow (3) Study (4) Speaker (5) Swift

20. Subtract:

```
 5 3 0 8
 x x 2 x
 -------
 3 4 [ ] 5
```

21.

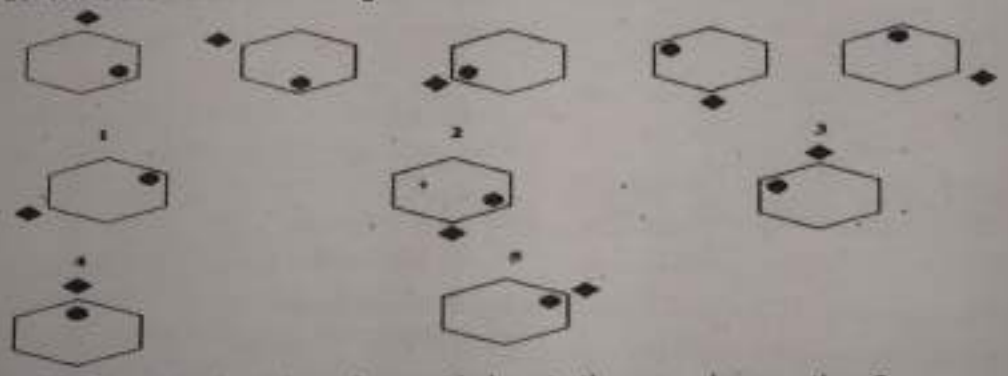

Write the number of the figure which will come next in the series:

22. Which group of numbers does not belong to the same class as others?

(1) 5212 (2) 7111 (3) 3214 (4) 1090 (5) 1608

23. Add:

```
 3 4 2
 5 x x
 -----
 [ ] 2 6
```

24.

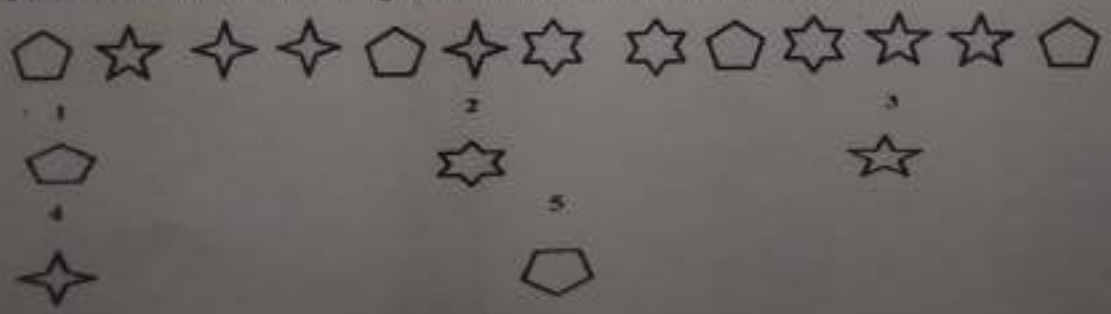

Write the number of the figure which will come next in the series:

ful

25.

Class A

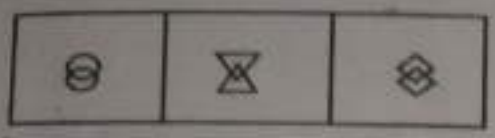

Class B

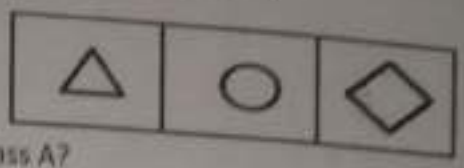

Which two of the following figures belong to Class A?

1 2 3 4

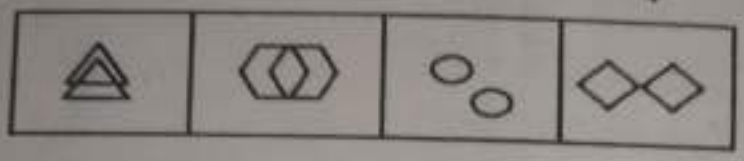

26. Write the number of the word which will come last in the dictionary?

(1) People (2) Calculator (3) Etiquette (4) Newspaper

27. Write the number of the word which will come last in the dictionary?

(1) Urgent (2) Utmost (3) University (4) Umbrella

28. Write the number of the correct choice.

How many 6's come just after 2 in the following numbers?

1 6 2 4 3 5 8 2 6 8 9 6 2 5 4 7 8 6 1 3 7 8 2 6 5 4 2 1 7 9 5 2 4 6 2 4 2 6 9 8

(1) 3 (2) 5 (3) 1 (4) 6

29. Write the number of the word which will come last in the dictionary?

(1) Traffic (2) Helicopter (3) Vaccination (4) Judgement

30. Write the number of the word which will come last in the dictionary?

(1) Name (2) Common (3) Things (4) Mouse

31. The underlined statement has four reasons for its justification. They are listed below the statement serially. Write the serial number of the reason you think correct.

Majority of the students in many schools do not pass in the final examination. Because:

(1) These schools should be closed down as these have become unproductive.

(2) The teachers of these schools should immediately be retrenched.

(3) These schools are following different syllabus.

(4) The students are not getting proper guidance from their teachers.

32. Write the number of the word which will come last in the dictionary?

(1) Queen (2) Watch (3) Ultimate (4) Xerox

33. Write the number of the correct choice.

Swathi started her bike at 20:30 and reached the destination at 22:00. Find how much time did she spend in her travel?

(1) 70 minutes (2) 150 minutes (3) 90 minutes (4) 30 minutes

34.

Class A

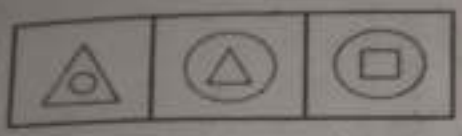

Class B

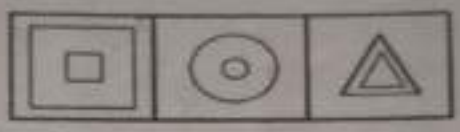

Which two of the following figures belong to Class A?

1 2 3 4

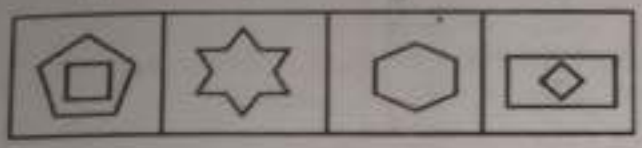

35.

Class A

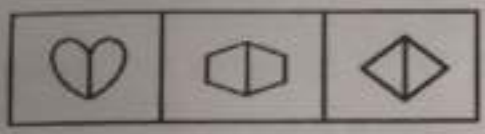

Class B

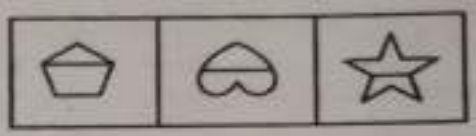

Which two of the following figures belong to Class A?

1 2 3 4

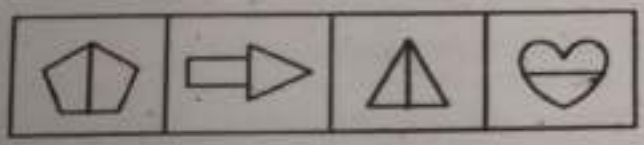

36.

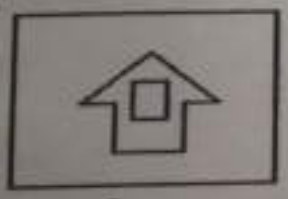

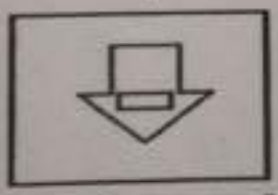

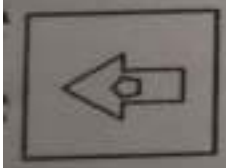

A

IS TO

B

AS

C

IS TO

1 2 3 4 5

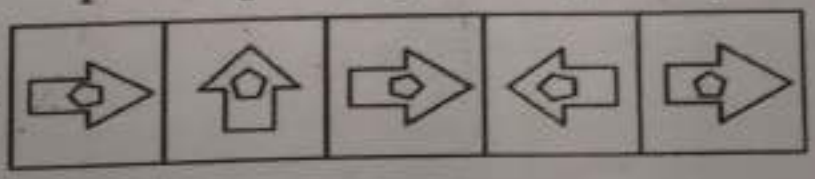

37. Weakling is to Daring as Dangerous is to _____.

(1) Hazardous (2) Perilous (3) Unthreatening (4) Detrimental (5) Wild

38.

Class A

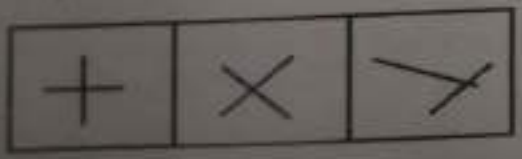

Class B

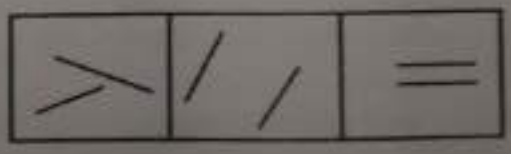

Which two of the following figures belong to Class A?

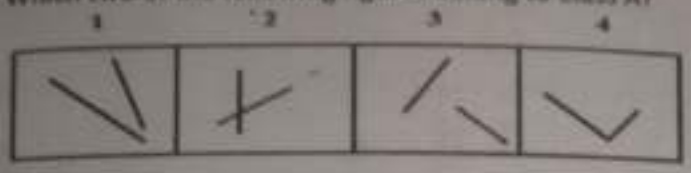

39.

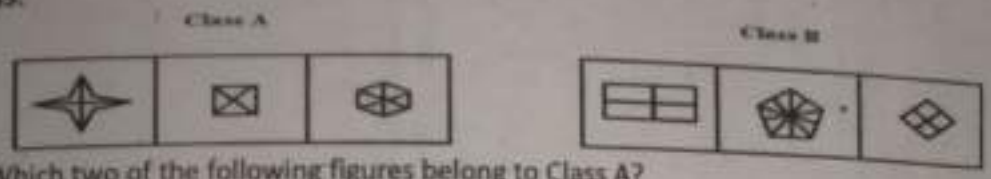

Which two of the following figures belong to Class A?

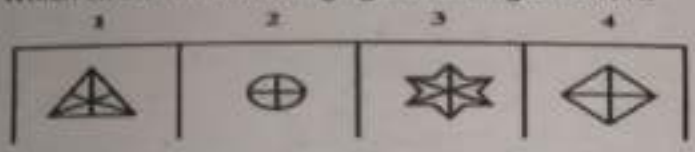

40. Which word does not belong to the same class as others?

(1) Can (2) Pot (3) Mug (4) Tank (5) River

41. Write the SECOND letter of the rearranged word.

HTNAEPEL is the national animal of Thailand.

42. Write the LAST letter of the rearranged sentence.

Ladakh is Anjali by to road going

43.

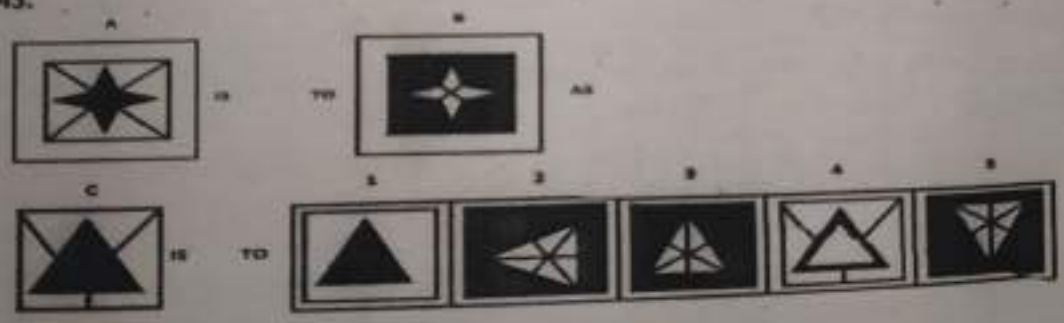

44.

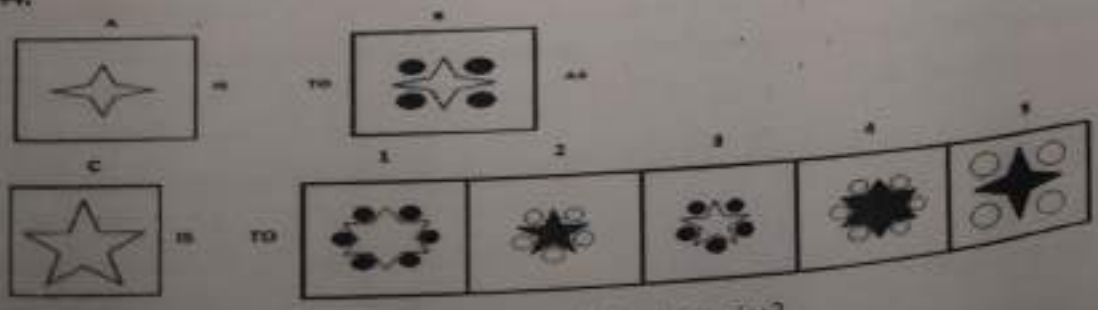

45. Which two numbers will come next in the following series?

1, 6, 10, 5, 10, 14, 7, 12, 16, _____, _____

46. Cow is to Moo as Bee is to _____.

(1) Quack (2) Cackle (3) Buzz (4) Sing (5) Tweet

47.

Class A

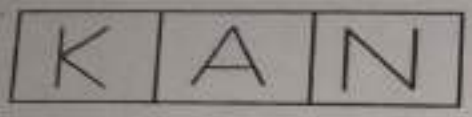

Class B

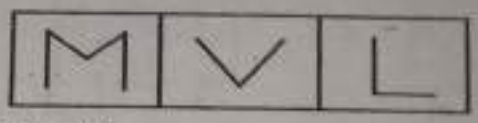

Which two of the following figures belong to Class A?

1 2 3 4

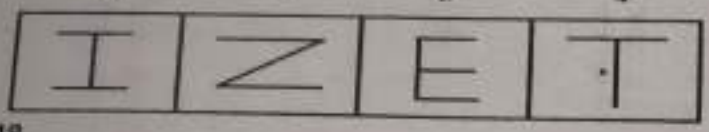

48.

Class A

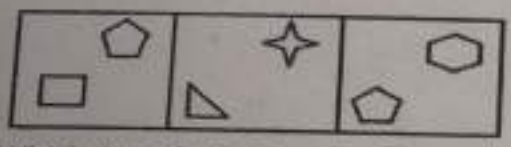

Class B

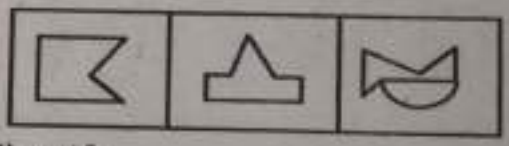

Which two of the following figures belong to Class A?

1 2 3 4

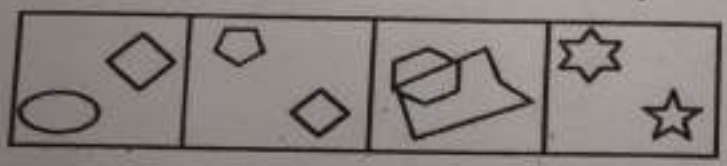

49. Which group of letters does not belong to the same class as others?

(1) RQNO (2) IHFG (3) MLJK (4) TSPQ (5) YXUV

50. Which word does not belong to the same class as the others?

(1) Knife (2) Parrot (3) Green (4) Lotus (5) Class