THE ONLY COACHING IN INDIA FOR CSIR LIFE SCIENCES CUM RESEARCH INSTITUTE

Let's Talk Academy

We maintain **THE TRADITION OF EXCELLENCE**

Once again LTA proves its supremacy in various Life Science Exams

Students Selected in CDRI Ph. D - 2018

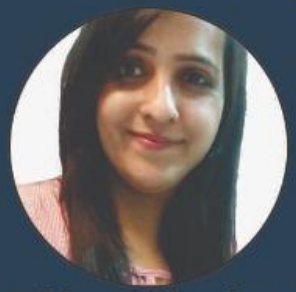
Nikita Sudarshan

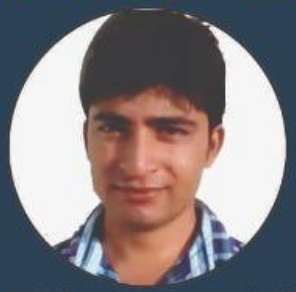
Krishna Kant Saini

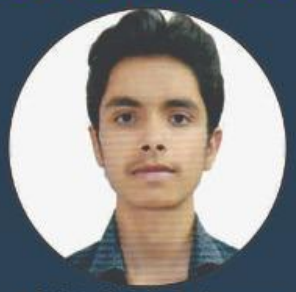
Abhishek Nirvan

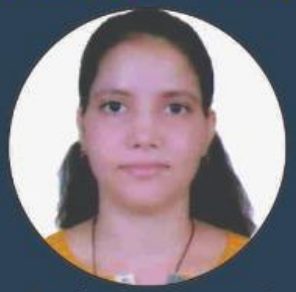
Archana Kumari

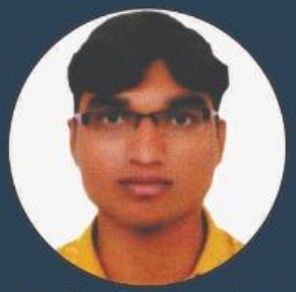
Kailash Katariya

Courses Offered : CSIR LIFE SCIENCE | DBT | GATE | M.Sc. ENTRANCE | Ph.D. ENTRANCE

Ask the EXPERT
even if you are not the student of LTA

Yes we are on Android APP also

Take 10-15 days Free Demo Class before going anywhere

Download the answer key within 24 hours from LTA website

LTA Books available on website free of cost

Online Test Series

Teaching through Scientific Attitude

Girls/Boys Hostels Available

Daily Question Practice Sheet & Weekly Test

DELHI CENTRE :
28/A, Jia Sarai Near IIT Delhi
Hauz Khas, New Delhi - 110016

JAIPUR CENTRE :
Krishna Tower , Gopalpura Flyover,
Manav Aashram, Main Tonk Road, JAIPUR

VARANASI CENTRE :
Sarweswary Hotel, 2nd Floor,
Madhav Market, Lanka, Varanasi
Mobile : +91 7309687851, 8687838306

www.letstalkacademy.com

Call : 09785333312, 09785333314

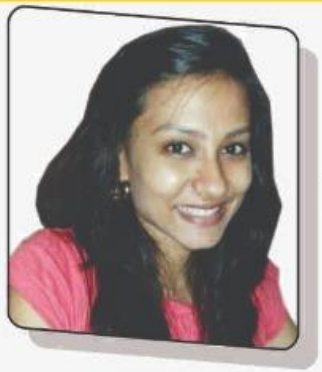

Deevanshi Gupta

Students selected in CSIR-NET/JRF in only B.Sc. Final Year

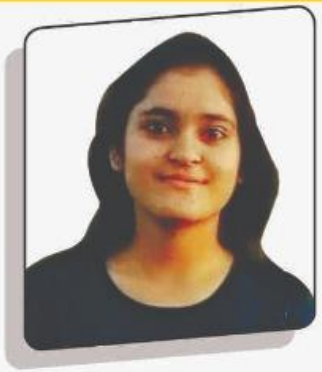

Sweety Meel

Students Selected in CSIR-NET/ JRF in M.Sc. Previous year (2nd semester) only

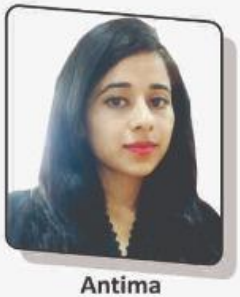

Antima
R. No. 319898
CSIR JRF 66

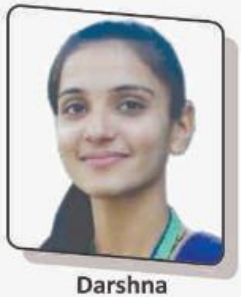

Darshna
R. No. 349020
CSIR JRF 58

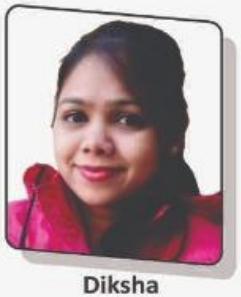

Diksha
R. No. 360819
CSIR NET 42

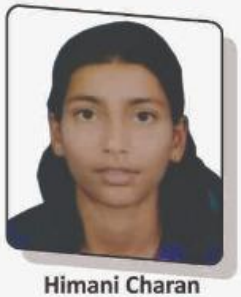

Himani Charan
R. No. 360875
CSIR JRF 89

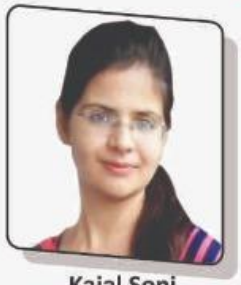

Kajal Soni
R. No. 325933
CSIR JRF 76

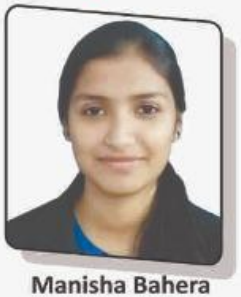

Manisha Bahera
R. No. 360822
CSIR JRF 27

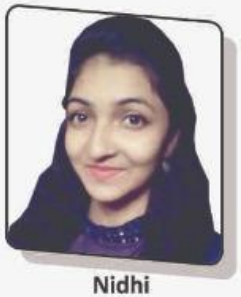

Nidhi
R. No. 360557
CSIR JRF 41

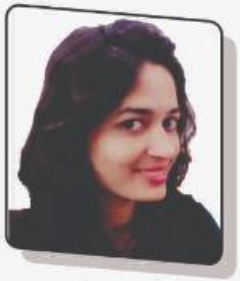

Poonam
CSIR NET

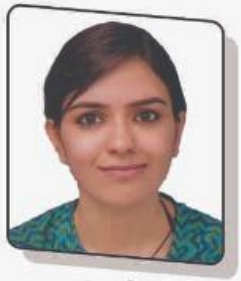

Pratibha
R. No. 348313
CSIR JRF 93

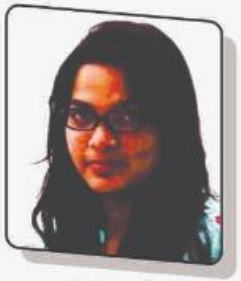

Priyanka
R. No. 348646
CSIR JRF 102

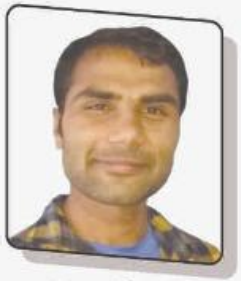

Ram Meena
CSIR JRF 152

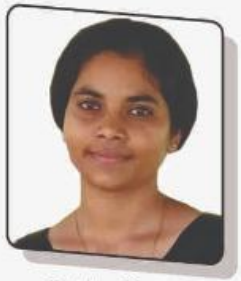

Rekha Verma
R. No. 348491
CSIR NET 93

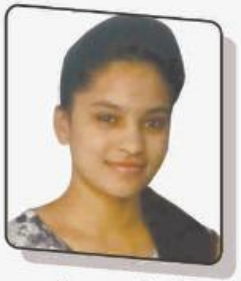

Suman Rout
ROLL No
CSIR NET

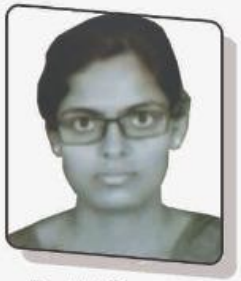

Surbhi Kumawat
R. No. 360629
CSIR JRF 74

Let's Talk Publication for CSIR NET & GATE (Life Sciences)

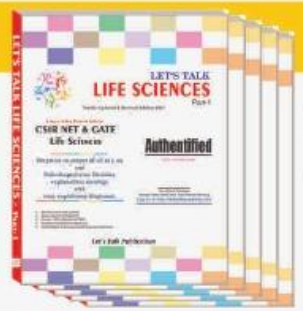

- Effortless and utile content.
- Easy explaining Diagrams.
- Covers 100% syllabus of CSIR.
- Contribution of renowned professors and teachers.

Stepwise concepts of all topics and Sub-chapterwise Division explanation strategy with easy explaining diagrams.

Also available on

amazon or flipkart.com

Authentified

- Effortless and utile content.
- CSIR Previous years solved papers.
- Covers 100% syllabus of CSIR and GATE.
- Questions practice for every unit.
- Short tricks to solve complicated questions.

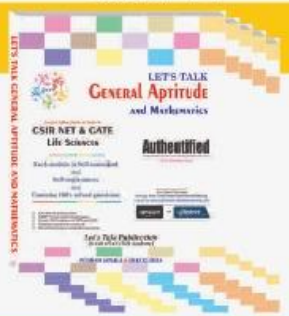

Students Selected in CSIR-NET/ JRF - 2016 (Total 70+)

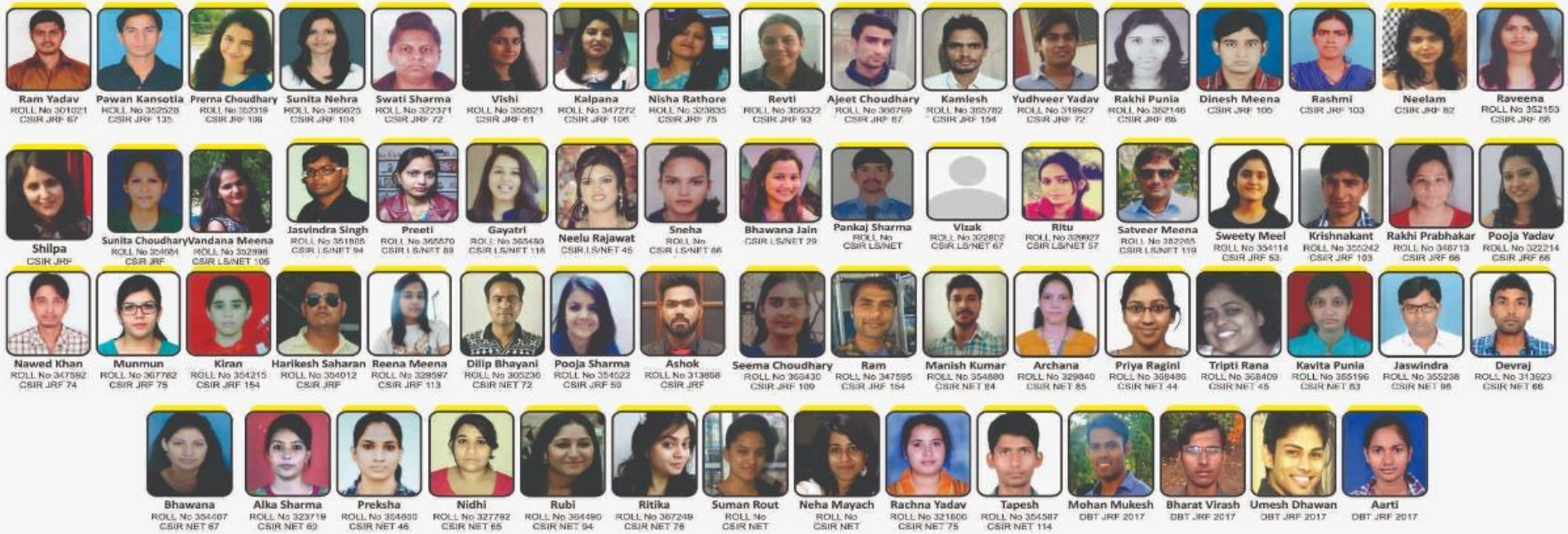

Students Selected in CSIR-NET/ JRF- June 2017 (Total 55+)

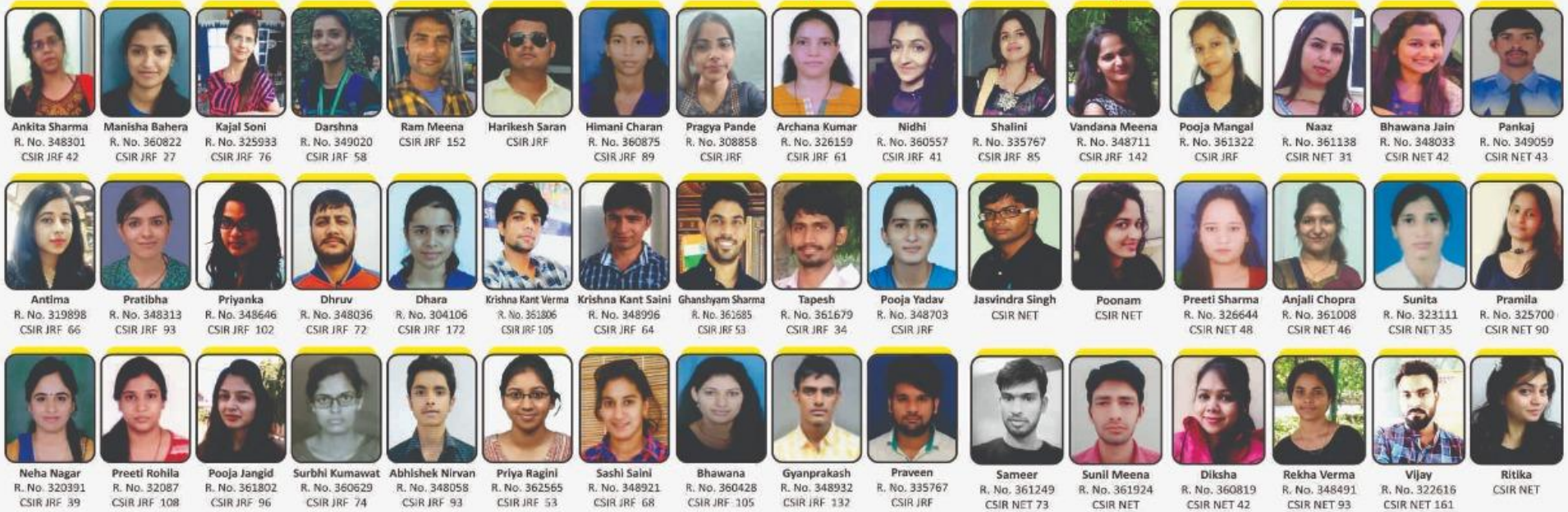

Students Selected in CSIR-NET/ JRF- December 2017 (Total 70+)

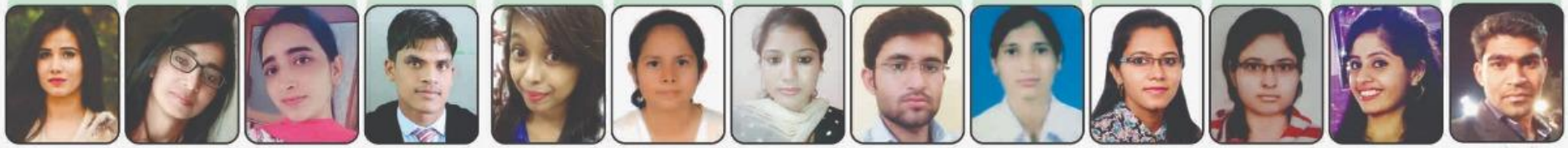

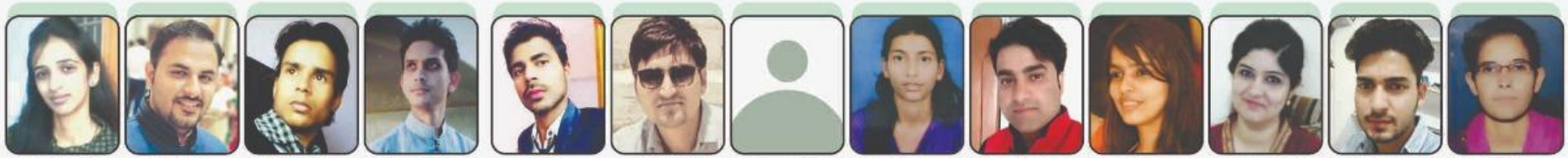

Shruti Singh R. No. 324931 CSIR JRF 99	Mamta Rani R. No. 315677 CSIR JRF 113	Neelam Rani R. No. 315871 CSIR NET 38	Ajay Kumar R. No. 372960 CSIR JRF 138	Carol Janis Bilung R. No. 372214 CSIR JRF 154	Divya Chouhan R. No. 306665 CSIR NET 89	Hemlata Singh R. No. 362333 CSIR NET 38	Kumbharam Chouchary R. No. 363717 CSIR NET 79	Sunita CSIR NET/JRF	Manisha Yadav R. No. 333057 CSIR JRF 98	Pavas Chouhan R. No. 330484 CSIR NET 29	Priti Sharma R. No. 380082 CSIR JRF 66	Ravi Raj R. No. 379994 CSIR JRF 115

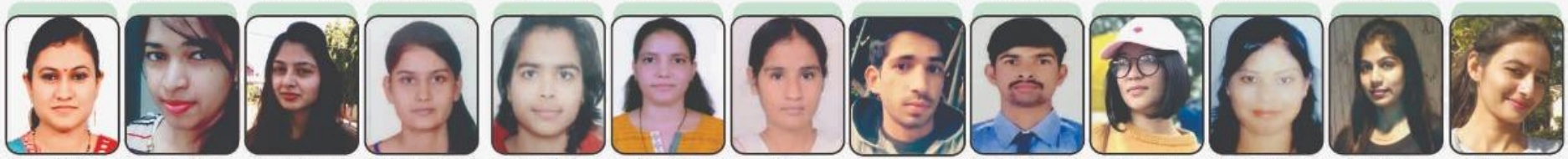

Sarita Yadav R. No. 372068 CSIR NET 68	Tejpal Yadav R. No. 327679 CSIR NET 77	Vikas Pandey R. No. 363371 CSIR NET 33	Vikram Meena R.No. 380773 CSIR NET 99	Amit R.No. 362517 CSIR JRF 91	Karmraj Meena R.No. 380505 CSIR NET 108	Nisha Meglani CSIR NET/JRF	Himani Charan R.No. 379565 CSIR NET/JRF 95	Om Prakash Jangid R. No. 333120 CSIR NET 66	Gurusha R.No. 325123 CSIR NET 47	Harshita Sharma R.No. 362109 CSIR NET/JRF	Upendra Meena R.No. 362858 CSIR NET 100	Kavita Maurya CSIR NET/JRF

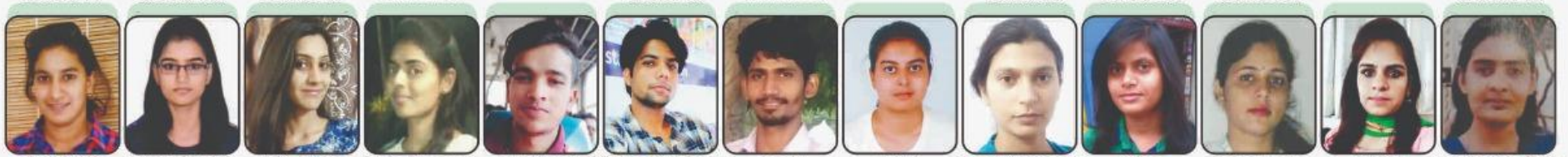

Divya Vastistha R. No. 323851 CSIR JRF 76	Anamika R. No. 379791 CSIR JRF 146	Pooja Jangid R.No. 363087 CSIR NET 65	Poonum Meena R.No. 381195 CSIR NET 99	Divya Yadav CSIR NET/JRF 109	Archana Kumar R. No. 334495 CSIR JRF 61	Rita R. No. 334127 CSIR JRF 116	Ashu Devraj DBT JRF	Pankaj Khandal R. No. 362737 CSIR JRF 83	Deachan R.No. 331367 CSIR JRF 143	Deepika Verma R. No. 381194 CSIR NET 63	Jyoti Yadav CSIR NET/JRF	Rekha Yadav R.No. 332579 CSIR NET 75

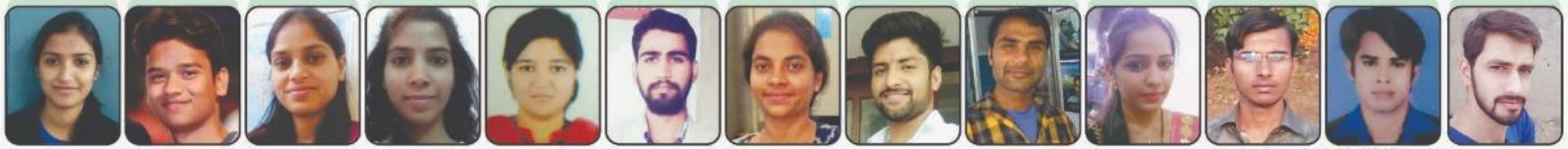

Sashi Saini R.No. 363070 CSIR JRF 39	Gunjan Koushik R. No. 379585 CSIR JRF 44	Anita Kataria CSIR NET/JRF	Neha Kumawat R.No. 363098 CSIR JRF 121	Raj Kumar R.No. 380876 CSIR NET 91	Krishna Kant Verma R.No. 334133 CSIR JRF 135	Tapesh R.No. 332733 CSIR JRF 77	Mitali R. No. 379592 CSIR NET 42	Suman Choudhury R.No. 362844 CSIR JRF 115	Priya R.No. 363501 CSIR JRF 144	Sudharshana R.No. 362282 CSIR JRF 111	Mamta R. No. 326417 CSIR NET 79	Seema Choudhury R. No. 368430 CSIR NET/JRF

Manisha Bahera CSIR NET/JRF	Lokesh R.No. 362986 CSIR JRF 111	Pinki R.No. 363917 CSIR JRF 160	Basanti R.No. 363883 CSIR JRF 122	Khusboo R.No. 363927 CSIR JRF 100	Nilesh Khandelwal R.No. 381862 CSIR JRF 59	Rekha R.No. 363039 CSIR JRF 124	Deshraj R.No. 332579 CSIR NET 75	Ram Meena R.No. 364060 CSIR JRF 88	Aaina R.No. 334236 CSIR JRF 70	Bharat Virash R. No. 362605 CSIR NET 89	Ashish K. Kansotiya R. No. 380789 CSIR NET 93	Sunil R. No. 380486 CSIR JRF 144

Part-A

1. What is the value of (1+3+5+7+..... + 4033) + 7983 x 2017?
   1. 20170000 2. 20172017
   3. 20171720 4. 20172020

   Answer (1)

2.

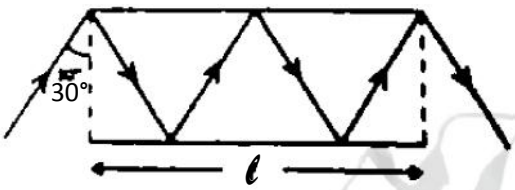

Path of a ray of light between two mirrors is shown in the diagram. If the length of each mirror is 'ℓ', what is the total path length of the ray between the mirrors?

   1. $\frac{3}{4}\ell$ 2. $\frac{4}{3}\ell$
   3. $\frac{3}{2}\ell$ 4. 2ℓ

   Answer (4)

3. In a group of 11 persons, each shakes hand with every other once and only once. What is the total number of such handshakes?
   1. 110 2. 121
   3. 55 4. 66

   Answer (3)

4. Suppose (i) "A*B" means "A is the father of B", (ii) "A Δ B" means "A is the husband of B", (iii) "A ∇ B" means "A is the wife of B" and (iv) "A $\square$ B", means "A is the sister of B". Which of the following represents "C is the father-in-law of the sister of D"?
   1. C ∇ E * F $\square$ D 2. C * E ∇ F $\square$ D
   3. C Δ E * F $\square$ D 4. C * E Δ F $\square$ D

   Answer (4)

5. In a 100 m race A beats B by 10 m B beats C by 5 m By how many meters does A beat C?
   1. 15.0 m 2. 5.5 m
   3. 10.5 m 4. 14.5 m

   Answer (4)

6. When a farmer was asked as to how many animals he had, he replied that all but two were cows, all but two were horses and all but two were pigs. How many animals did he have?
   1. 3 2. 6
   3. 8 4. 12

   Answer (3)

7. Nine-eleventh of the members of a parliamentary committee are men. Of the men, two-thirds are from the Rajya Sabha. Further, 7/11 of the total committee members are from the Rajya Sabha. What fraction of the total number are women from the Lok Sabha?
   1. 1/11 2. 6/11
   3. 2/11 4. 3/11

   Answer (1)

8. A librarian is arranging a thirteen-volume encyclopaedia on the shelf from left to right in the following order of volume numbers: 8, 11, 5, 4, 9, 1, 7, 6, 10, 3, 12, 2. In this pattern, where should the volume 13 be placed?
   1. Leftmost 2. Rightmost
   3. Between 10 and 3
   4. Between 9 and 1

   Answer (3)

9. Pick the correct statement :
   1. The sky is blue because Sir C.V. Raman gave the correct explanation.
   2. Copernicus believed that the Sun, and not the Earth, was at the centre of the Solar system.
   3. The sky appears blue when seen from the Moon.
   4. No solar eclipse is visible for an astronaut standing on the Moon.

   Answer (2)

10. What is the last digit of $(2017)^{2017}$?
   1. 1 2. 3
   3. 7 4. 9

   Answer (3)

11. The university needs to appoint a new Vice Chancellor which will be based on seniority. Ms. West is less senior to Mr. North but more senior to Ms. East. Mr. South is senior to Ms. West but junior to Mr. North. If the senior-most declines the assignment, then who will be the new Vice Chanceller of the University?
   1. Mr. North 2. Ms. East
   3. Ms. West 4. Mr. South

   Answer (4)

12. The prices of diamonds having a particular colour and clarity are tabulated below:

Weight of diamond (in carats)	Price of diamond (in rupees/carat)
0.25	1 lakh
0.5	2 lakh
1	4 lakh
2	8 lakh

How many 0.25 carat diamonds can be purchased for the price of a 2 carat diamond?

1. 8 2. 16
3. 32 4. 64

Answer (4)

13. In a sequence of 24 positive integers, the product of any two consecutive integers is 24. If the 17th member of the sequence is 6, the 7th member is

1. 24 2. 4
3. 6 4. 17

Answer (3)

14. Mohan lent Geeta as much money as she already had. She then spent 10. Next day, he again lent as much money as Geeta now had, and she spent 10 again. On the third day, Mohan again lent as much money as Geeta now had, and she again spent 10. If Geeta was left with no money at the end of the third day, how much money did she have initially?

1. 11.25 2. 10
3. 7.75 4. 8.75

Answer (4)

15.

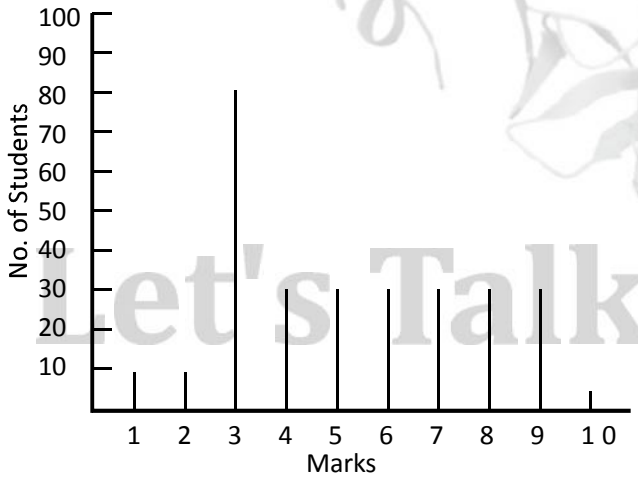

The distribution of marks of students in a class is given by the following chart

If 3.30 marks is the passing score in a 10 mark question paper, which of the following is false?

1. Majority of the students have scored above the pass mark
2. Mode of the distribution is 3
3. Average marks of passing students is above 55%
4. Average marks of students who have failed is below 20%

Answer (4)

16. If all the angles of a triangle are prime numbers, which of the following could be one such angle?

1. 89° 2. 79°
3. 59° 4. 29°

Answer (1)

17. A water tank that is 40% empty holds 40 L more water than when it is 40% full. How much water does it hold when it is full?

1. 100 L 2. 75 L
3. 120 L 4. 200 L

Answer (4)

18. How much gold and copper (in g), respectively, are required to make a 120 g bar of 22 carat gold?

1. 90 and 30 2. 100 and 20
3. 110 and 10 4. 120 and 0

Answer (3)

19.

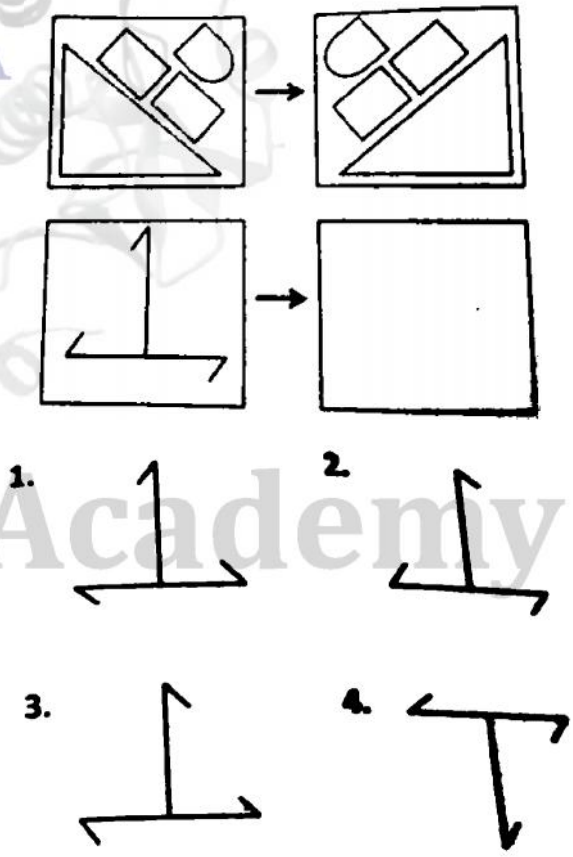

Which should be the correct pattern in the empty square?

Answer (3)

20. Areas of the three rectangles inside the full rectangle are given in the diagram.

	8
12	4

What is the area of the full rectangle?

1. 36 2. 48

3. 72 4. 96

Answer (2)

Part-B

21. The [OH] of 0.1 NHCL solution is
    1. 10^{-14}M 2. 10^{-13}M
    3. 10^{-12}M 4. 10^{-7}M

    Answer (2)
22. Ability of a membrane protein to span the lipid bilayer strictly depends on the presence of
    1. Zinc finger domain
    2. α helices
    3. parallel β sheet
    4. antiparallel β sheet

    Answer (2)
23. Which one of the listed below is a P-type ion transporter?
    1. Mg^{+2} and Fe^{+2} 2. Mg^{+2} and Fe^{+3}
    3. Mg^{+2} and CI 4. Na^{+}–K^{+}, Ca^{+2} and H^{+}

    Answer (4)
24. The cell maintains a high concentration of protons inside the lysosome because of
    1. antiporter in the lysosomai membrane
    2. ATP-powered proton pump in the lysosomal membrane
    3. facilitated diffusion proton channel in the lysosomal membrane
    4. Facilitated diffusion proton uniporter in the3 lysosomal membrane

    Answer (2)
25. It is known that theree is a large difference in the DNA content between two organisms with similar developmental complexity. This is due to large differences in the number of
    1. transposable elements, repetitive DNA and coding sequences
    2. transposable elements and repetitive DNA
    3. introns and coding sequences
    4. introns and transposable elements

    Answer (2)
26. A uracil containing plasmid was constructed and was used in transformation into the wild type (img) and uracil-N-glycosylase mutated (ung) E.coli cells and scored for transformats in the presence of appropriate statements correctly deseribes the experimental outcome?
    1. ung^{+} cells will have fewer transformants compared to ung^{-} cells.
    2. ung^{+} cells will give fewer transformants compared to ung^{-} cells.
    3. No transformants will be obtained in ung^{-} cells as uracil excision repair will not occur and the plasmid would not replicate.
    4. Presence of uracil in DNA is unnatural and the plasmid DNA with uracils in it will not produce transformants in either ung^{+} or ung^{-} cells.

    Answer (1)
27. Which one of the following peptides car coexist in both cis– and trans conformation?
    1. Ala–Ala–$CONH_2$ 2. Pro-Gly-$CONH_2$
    3. Asn–Gly–$CONH_2$ 4. Val–Pro–$CONH_2$

    Answer (2)
28. Which one of the following statements is NOT correct?
    1. Allosterie enzymes do not obey Michaelis-Menten kineties.
    2. The free-energy change provides information about the spontaneity but not rate of a reaction.
    3. Competitive and non-competitive inhibitions are kinetically indistinguishable.
    4. A Kem/KM (M^{-1} S^{-1}) of ~2 x 10^{8} for an enzyme indicates that the value is close to diffusion-controlled rate of encounter.

    Answer (3)
29. Which one of the following pair of amino acids are glucogenic and ketogenic in nature?
    1. Alanine and Lysine
    2. Lysine and Leucine
    3. Isoleucine and Phenylatanine
    4. Aspartate and Lysine

    Answer (1 and 4)
30. Cervical cancer-causing papilloma virus produces two oncoproteins E6 and E7 which are responsible for interfering with cell cycle regulation by
    1. inactivating pRb and p53, respectively
    2. modulating p53 and pRb, respectively
    3. binding to cyclin D1 and CDK4
    4. activating expression of p21

    Answer (2)
31. Which one of the following permits the rapid diffusion of small, water-soluble molecules between the cytoplasm of adjacent cells?
    1. Tight junctions 2. Anchoring junctions
    3. Adherens junctions
    4. Gap junctions

    Answer (4)
32. Which one of the following is NOT true for alternative pathway of complement activation?
    1. Alternative pathway uses the same membrane-attack complex as the classical pathway
    2. Alternative pathway does not require antigen-antibody interactions.
    3. Alternative pathway produces C3 by the same route as the classical pathway
    4. Certain microbial surfaces have physico-chemical properties that may result in activation of alternative pathway.

    Answer (3)
33. E. coli takes 40 min. to duplicate its genome using a bi-directional mode of replication. If E. coli were to use uni-directional mode of replication to sysnthesize a full copy of DNA complementary to just one of the strands of the genome, it would take

1. 40 min 2. 80 min
3. 20 min 4. 60 min

Answer (2)

34. Transcriptional regulation of trp operon by tryptophan involves binding of tryptophan to
    1. the repressor protein and inhibition of transcription by its interaction with the operator region.
    2. RNA polymerase and inhibition of transcription.
    3. the repressor protein leading to structural changes and its degradation by proteases.
    4. the repressor protein leading to its interaction with the sigma subunit and inhibition of transcription.

    Answer (1)

35. Phosphorylation of eIF2 α subunits (at Ser5I) leads to
    1. inactivation of Met-tRNA1 binding activity of eIF2B.
    2. sequestration of eIF2B because of tight binding between eIF2 and eIF2B.
    3. degradation of eIF2B.
    4. enhanced guanine exchange activity of eIF2B.

    Answer (2)

36. If a disease caused by an intracellular pathogen is associated with host anti inflammatory response, which one of the following may lead to an effective therapeutic approach?
    1. Treatment with TGF-β
    2. Treatment with macrophage activating agent
    3. Depletion of IFN-γ from the system
    4. Treatment with IL-4 and IL-10

    Answer (1)

37. Which one of the following secondary metabolites it characterized by the presence of a central carbon atom that is bound by a sulphur to a glycone group and by a nitrogen to a sulfonated axime group?
    1. Alkaloids 2. Terpenes
    3. Phenolics 4. Glusosinolates

    Answer (4)

38. Dark grown Arabidopsis seedlings show 'triple response' when exposed to ethylene hormone. Which one of the following options is characteristic of 'triple response"?
    1. Reduced shoot elongation, increased shoot thickness and tightening of apical hook.
    2. Reduced shoot elongation. reduced shoot thickness and loosening of apical hook.
    3. Increased shoot elongation, increased shoot thickness and loosening of apical hook.
    4. Increased shoot elongation, reduced shoot thickness and tightening of apical hook.

    Answer (1)

39. Brassinosteroids are a group of steroid hormones that function in a variety of cellular and developmental contexts in plants. Which one of the following acts as an inhibitor of the brassinostcroid receptor?
    1. BRI 1 2. BKI 1
    3. BAK 1 4. BSK 1

    Answer (2)

40. Which one of the following metabolites moves from mitochondria to peroxisome during the operation of the C_2 oxidative photosynthetic cycle?
    1. Glycerate 2. Glycolate
    3. Glycine 4. Setine

    Answer (4)

41. Sympathetic post-ganglionic neurons that are cholinergic, innervate
    1. sweat glands 2. parotid glands
    3. hair follicles 4. pancreas

    Answer (1)

42. Fertilization in sea urchin eggs involves Ca^{2+} release from the endoplasmic reticulum for cortical granule reactivation. The major molecule responsible for releasing Ca^{2+} from intracellular stores is
    1. zona pellucida glycoproteins
    2. protamines
    3. inositol 1, 4, 5-trisposphate
    4. N-acetylglucosaminidase

    Answer (3)

43. What is the observed phenotype when the *ultrabithorax* gene is deleted in *Drosophila*?
    1. the third thoracic segment is transformed into another second thoracic segment resulting in a fly with four wings.
    2. Since it specifies the second thoracic segment, instead of antenna leg grows out of the head socket.
    3. Since it specifies the third thoracic segment, a fly with two pairs of halters develop.
    4. Since this gene fails to be expressed in the second thoracic segment, the antennae sprout in the leg position.

    Answer (1)

44. Which one of the following statements with respect to amphibian development is correct?
    1. The oronizer is itself' induced by the Nieuwkoop Centre located in the dorsal-- most mesodermal cells.
    2. The organizer functions by seeretintJTh proteins like Noggin, Chordin and Follistatin that blocks BMP signal that would otherwise dorsalize the mesoderm.
    3. In the presence of BMP activators the ectodermal cells form neural tissue.
    4. Wnt signalling causes a gradient of β-catenin along the anterior-posterior axis of the neural tube that appears to specify the regionalization of the neural tube.

    Answer (1)

45. Which one of the following statements related to

components/features of senescence in plants is INCORRECT?

1. Programmed cell death in plants may generate functional cells or tissues.
2. Senescence can he induced by application of cytokinins and delayed by overexpression of salicylic acid.
3. Plants defective in autophagy demonstrate accelerated plant senescence.
4. Leaf senescence is regulated by NAC and WRKY genes families.

Answer (2)

46. In an oranism. allele for red eye colour is dominant over the allele for white eye colour. A cross is made between a white eyed male and a red eyed female. In the progeny all males are red eyed while the females are white eyed. The reciprocal cross leads to all red eyed progeny. Based on the above information which one or the following conclusions is correct?
    1. This is a sex-limited trait, and the male is the homomorphic sex
    2. This is a sex-linked trait, with male being the homomorphic sex
    3. This is a sex-linked trait, with female being the homomorphic sex
    4. This is a case of autosomal inheritance, with incomplete penetrance

    Answer (4)

47. Melanopsin is found in which cell of the retina?
    1 Cones 2. Rods
    3. Ganglion cells 4. Bipolar cells

    Answer (3)

48. Prestin, a membrane protein, is found in which one of the following cells of the organ of Corti?
    1. Inner hair cells
    2. Inner phalangeal cells
    3. Outer hair cells
    4. Outer phalangeal cells

    Answer (3)

49. Two individuals A and B, each of 75 kg body weight, have similar volume of body water. Both of them had high salt snack. however, individual A also had a glass of alcoholic drink. Based on this information, which one of the following statements is true?
    1. A will have lower circulating level of antidiuretic hormone (ADH) than B
    2. B will have lower circulating level or ADH than A
    3. The level of ADH will not change in these two individuals
    4. The reabsorption of water in kidney will be more in A than 13

    Answer (1)

50. An intron was cloned within a transposable element. Absence of the intron following transposition of the element, will indicate that it
    1. follows conservative mode of transposition
    2. follows replicative mode of transposition
    3. is a retrotransposon
    4. is an insertion element

    Answer (3)

51. A male snail homozygous for dextral alleles is crossed with a female homozygous for sinistral alleles. All the F1 individuals showed sinistral phenotype. When F1 progeny snails were self fertilized all individuals of F2 progeny had dextral coiling. This experiment demonstrated.
    1. dominant epistasis as dextral allele is dominant over sinistral allele
    2. recessive epistasis as in F2 dextral allele appeared in homozygous condition
    3. maternal effect as the nuclear genotype of the F1 mother has governed the phenotype of the F2 individuals.
    4. maternal inheritance as the mitochondrial genes of the F1 mother has governed the phenotype of the F2 individuals.

    Answer (3)

52. Bipinnaria and brachiolaria are the larval forms of
    1. Crustacea
    2. Artropoda and Mollusea, respectively
    3. Ophiuroidea and Holothuroidea, respectively
    4. Asteroidea

    Answer (4)

53. In a sample from a population there were 65 individuals with BB genotype. 30 individuals with Bb genotype and 15 individuals with bb genotype. The frequency of the 'b' allele is
    1. 0.59 2. 0.27
    3. 0.41 4. 0.73

    Answer (2)

54. Ruderal species are those which are found in the environments with
    1. low disturbance, high competition
    2. high disturbance, low competition
    3. low disturbance, low competition
    4. high disturbance, high competition

    Answer (2)

55. Scientists discovered two new plant species, 'A" and "B" that look similar except that, species "A" bears flowers and leaves that are twice the size of those in species "B". Which method should the scientists use to appropriately investigate if species "A" is a result of gene duplication in species "B"?
    1. Sequence similarity, gene structure and gene size.
    2. Plant size, physical proximity of gene and genome size.
    3. Sequence similarity, physical proximity, of gene, genome size.
    4. Sequence length, gene structure and chromosome count.

Answer (1)

56. A group of palaeontologists digging in an area discovers a pre-historic human burial site. The same group, while exploring a nearby area, discovered fossil remains of what appeared to be more than 100 million year old dinosaur bones. Which of the following combinations of modern radio-metric dating techniques should they, use to calculate the age of these fossils most accurately'?
    1. ^{14}C dating for human remains and ^{235}U dating for dinosaur remains
    2. ^{87}Rb dating for both human and dinosaur remains
    3. ^{14}C dating for both human and dinosaur remains
    4. ^{129}I dating for human remains and ^{129}Xe for dinosaur remains

Answer (1)

57. Given below are statements related to the two competing hypotheses on the origin of modern humans; the Out-of-A frica hypothesis and the multi-regional hypothesis. Which of the following statements is INCORRECT?
    1. Both the hypotheses support that *Homo erectus* originated in Africa and expanded to Eurasia.
    2. Mitochondria, DNA (mtDNA) and Y chromosome DNA evidence support the 'Out-of-Africa' hypothesis.
    3. The principal conflict between the mo hypotheses is that multi-regional hypothesis does not support African origin of *Homo erectus*.
    4. The multi-regional hypothesis states that independent multiple origins occurred in the million years since *Homo erectus* came out of Africa.

Answer (3)

58. Which one of the following statements is TRUF for positive-frequency dependent selection?
    1. Fitness of a genotype increases as it becomes less common.
    2. Fitness of a genotype increases as it becomes more common.
    3. Fitness of genotype decreases as it becomes less common.
    4. Fitness of a genotype decreases as it becomes common and g ast gets fixed.

Answer (2)

59. The animals belonging to phylum Onychophora
    1. have arthropodan characteristics and thus also considered as a class of Arthropoda
    2. have both annelidan and arthropodan characteristics
    3. have both arthropodan and molluscan characteristics
    4. serve as a connecting link between Annelida and Mollusca

Answer (2)

60. Which one of the following parameters is NOT used in phenetic classification of bacteria?
    1. trophism
    2. susceptibility of a bacteria to a particular bacteriophage
    3. reaction to a particular antibody
    4. I6S rRNA sequence

Answer (4)

61. Which of the following groups represents SAR clade of protists?
    1. Euglenozoans, Red algae, Parabasillds
    2. Brown algae, Forams, Radiolarians
    3. Slime moulds, Entamoebas, Diplomonads
    4. Charophyes, Choanoflagellates, Tubulinids

Answer (2)

62. Given below are biodiversity hotspots in decreasing order of endemic plant species recorded in them. Select the correct order.
    1. Western Ghats and Sri Lanka > Indo-Burma > Sundaland > Philippines
    2. Philippines > Sundaland > Indo-Burma > Westem Ghats and Sri Lanka
    3. Sundaland > Indo-Burma > Philippines > Western Ghats and Sri Lanka
    4. Western Ghats and Sri Lanka > Sundaland > Philippines > Indo-Burma

Answer (4)

63. Which of the following options lists ecosystems in increasing order of plant productivity per day per unit leaf area?
    1. Tropical forests, hot deserts, temperate forests
    2. Hot deserts, temperate forests, tropical forests
    3. Hot deserts, temperate grasslands, tropical forests
    4. Tropical forests, temperate grasslands, hot deserts

Answer (2)

64. A general increase in the average body mass of animal population within a species with latitude is known as
    1. Allen's rule 2. Bergmann's rule
    3. Allee effect 4. Hamilton's rule

Answer (2)

65. Following are statements to depict relationship among measures of central tendency in a skewed dataset :
    A. In positively skewed datasets, mean > median > mode
    B. In positively skewed datasets, mode > median > mean
    C. In negatively skewed datasets, means > median > mode
    D. In negatively skewed datasets, mode > median > mean

Which of the above statements are TRUE?

1. A and B 2. A and C
3. B and D 4. A and D

Answer (4)

66. The MALDI mass spectrum of a peptide gave a single peak with M/z of 2000. The ESI mass spectrum of the same peptide gave multiple peaks. These observations indicate that
    1. degradation has occurred while acquiring ESI mass spectrum
    2. multiple charged species of the same compound are obseerved in the ESI spectrum
    3. the sample is impure
    4. ESI induces polymerization of the peptide

    Answer (2)

67. Protein conformational dynamics CANNOT be determined by which one of the following techniques
    1. NMR spectroscopy
    2. Differential scanning calorimetry
    3. Mass spectroscopy
    4. Fluorescence microscopy

    Answer (2)

68. Given below are a few statements on *Agrobacterium* mediated transformation of plants. Which one of the following statements is CORRECT?
    1. T-DNA transfer occurs from left border to right border.
    2. The *gfp* reporter gene can never be used for selection of transgenic plants.
    3. Transformation frequencies will decrease on overexpression of virulence genes.
    4. Host plant genes play an important role in influencing transformation frequencies.

    Answer (4)

69. Which one of the following assay systems can specifically detect apoptotic cells?
    1. Tetrazolium dye (MTT) based colorimetric assay
    2. FITC – annexin V based FACS analysis
    3. ^{51}Cr release assay
    4. Trypan blue exclusion assay

    Answer (2)

70. From the various techniques listed below, which one CANNOT be used to precisely map the transcription start-site of a gene?
    1. S I Mapping
    2. Sequencing the region downstream of promoter
    3. 5' RACE
    4. Primer Extension Method

    Answer (2)

Part-C

71. Two liposome preparations ("X" and "Y") are made using basic lipid composition as phosphatidylcholine (PC) and cholesterol (Chol). In "Y" a ganglioside (asialo-GM_1) is incorporated during the preparation besides PC and Chol. In an attempt to find out the localization of asialo-GM_1 in the membrane bilayer of "Y" (taking "X" as a negative control) and considering liposome as a true depiction of lipid bilayer structure of cellular membrane, following regents are provided as probes:
    A. Phospholipase A
    B. Galactose binding lectin
    C. Exoglycosidase
    D. Cyclodextrin

    Choose the most appropriate reagent(s) from the above list to ascertain the localization of asialo-GM_1.

    1. Only A 2. Both C and D
    3. Both B and C 4. Both A and D

    Answer (*)

72. Genes translocated to the heterochromatic regions of chromosomes are silenced. In S. pombe, a translocation event was detected wherein a gene of interest was translocated to the centromere region and is silenced. Mutagenesis leading to loss of function of the following target genes was done to allow expression of the gene of interest from its new locus.
    A. Mutation in histone decetylase (Clr3).
    B. Mutation in histone acetyltransferase (HAT-8).
    C. Mutation in histone H3 lysine 9 methyl transferase (Clr4).
    D. Loss of Dicer, an RNA processing enzyme.

    Which of the above events could allow the expression of this gene from the centromeric region?

    1. A, B and C 2. A, C and D
    3. B and C only 4. A and C only

    Answer (4)

73. A group of scientists performed an experiment where they artificially fused mouse cells with monkey cells. The resulting fused cells were labelled with fluorescent ly tagged antibodies against mouse and monkey surface receptor proteins, X and Y respectively. At the time 0 minute just after fusion events, two receptors were confined to their own half in the heterokaryon. However, such surface receptors (X and Y) intermixed on the cell surface after 60 minutes. Which one of the given statements correctly reflects the outcome of the experiment?
    1. The proteins in cytoplasm are in a dynamic state.
    2. The proteins on the membrane surface arc in a dynamic state.
    3. Surface membrane proteins exchange with the cytosolic proteins.
    4. Membrane surface proteins are in a static phase.

    Answer (2)

74.

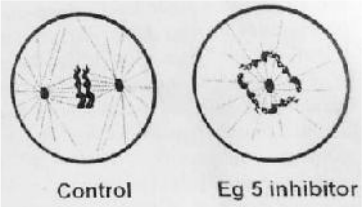

Eg5 is a well-studied protein in Xenopus. To understand the function of Eg5 in mammalian cells,

a team of researchers treated mammalian cells during late G2 phase with Eg5-inhibitor. The following diagrams represent images of mitotic cells.

Based on the above information, what function might be attributed to Eg5 during mitosis?

1. Eg5 inhibits actin dynamics.
2. Eg5 can activate GPCR signalling.
3. Eg5 has motor activity.
4. Eg5 can impact mitochondrial dynamics.

Answer (1)

75.

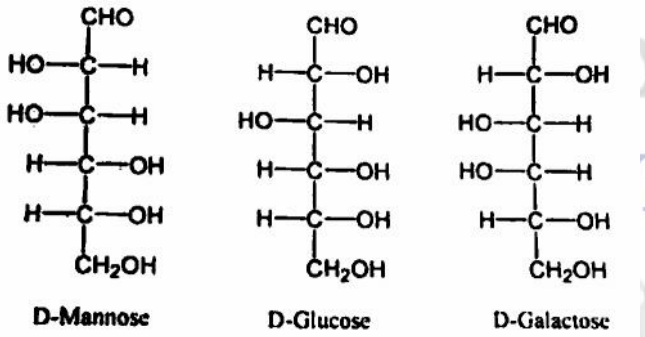

Following are structures of stereoisomers of aldohexoses which differ in the stereochemistry

Based on above structures, following information was given below :

A. D-glucose and D-mannose are epimers because they differ in the stereochemistry at C-2 position.
B. D-glucose and D-galactose are epimers because they differ in the stereochemistry at C-4 position.
C. D-mannose and D-glucose are epimers because they differ in the stereochemistry at C-3 position.
D. D-galactose and D-glucose are epimers because they differ in the sterochemistry at C-5 position.

Choose one of the correct combinations of above statements :

1. A and B 2. C and D
3. B, C and D 4. A and D

Answer (1)

76. Following statements are made related to protein structure

A. The hydrogen bonding patterns between the CO and NH groups are :
$n \rightarrow n+3$ in α-helix; $n \rightarrow n+4$ in 310 helix and $n \rightarrow n+5$ in π-helix.
B. In a β turn, there are 10 atoms between the hydrogen bond donor and acceptor.
C. In a γ trun, there are 6 atoms between the hydrogen bond donor and acceptor.
D. Parallel sheets have evenly spaced hydrogen bonds, which bridge the strands at an angle.

Which one of the following combinations of above statements is correct?

1. A and C 2. A and B
3. C and D 4. B and D

Answer (4)

77. The following statements are made on nucleic acid structure :

A. In the B-form of DNA, the sugar pucker is C2' endo.
B. In RNA, the sugar pucker is C3' exo.
C. The wobble base pair is formed between G and A in RNA.
D. A change in the sugar pucker from C2' endo in the B form of DNA to C3' endo alters the width and depth of the major groove.

Which one of the following combinations of above statements is correct?

1. A and C 2. B and D
3. A and D 4. B and C

Answer (3)

78. The Vmax and Km from a Lineweaver-Burk plot of an enzyme reaction where 1/v = 40 μM–1 min at 1/[S] = 0 and 1/[S] = –1.5 x 102 mM–1 at 1/v = 0 are

1. 0.025 μM min^{-1} and 0.67 x 10^{-2} mM
2. 0.025 μM^{-1} min and 0.67 x 10^{-2} mM^{-1}
3. 0.025 μM min^{-1} and 1.5 x 10^{2} mM–1
4. 0.038 μM min^{-1} and 0.67 x 10^{-2} mM

Answer (1)

79. From the following statements :

A. Biosynthesis of proteins and nucleic acids from precursors results in production of chemical energy in the form of ATP, NADH, NADPH and $FADH_2$.
B. The spontaneity of a rcaction in cells does not depend whether ΔG^0 for the reaction is positive or negative.
C. Both oxidative phosphorylation and photo-phosphorylation involve oxidation of H2O to O_2.
D. Only chemical potential energy contributes to proton motive force in mitochondria.

Which one of the following combinations represents all INCORRECT statements?

1. A, B, C 2. B, C, D
3. A, B, D 4. A, C, D

Answer (1)

80. Match the enzymes in Column A with their respective biological function in Column B:

	Column A		Column B
A	Lipases	i.	Catalysis of ATP-dependent translocation of the aminophospholipids, phosphatidyleth-

			anolamine and phosphatidylserine from the extrancellular to the cytosolic leaflet of the plasma membrane
B	Flippases	ii.	Catalysis of ATP-dependent translocation of plasma membrane phospholipids from the cytosolic to the extracellular leaflet.
C	Floppases	iii.	Catalyze hydrolysis of triacylglycerols.
D	Scramblases	iv.	Catalyze the movement of any membrane phospholipid across the bilayer down its concentration gradient.

Choose the correct combinations of answers from the options given below :

1. A – iii, B – i, C – ii, D – iv
2. A – i, B – iii, C – iv, D – ii
3. A – iv, B – ii, C – i, D – iii
4. A – ii, B – iv, C – iii, D – i

Answer (1)

81. An integral membrane protein (P) has been identified as a cell surface protein of hepatocytes and assigned to bind to hepatitis B virus (HBV) and promote its entry into cytosol. Upon binding to HBV particles, the C-terminal of P interacts with F-actin in the cytosol and in turn, helps in the entry of the HBV particles. P was successfully cloned and expressed in animal cells in culture wherein its N-terminal is exposed on the surface while the C-terminal resides in the cytosol. The recombinant protein P so expressed retains its complete structure and function. From the list of experiments given below, which one of the experiments will you perform to show that C- terminal of the protein P via interacting with F-actin helps in HBV entry?

1. Incubating radiolabelled HBV with hepatocytes in culture and follow up its association with F-actin by immuno-precipitation analysis using anti-F-actin antibody.
2. Incubating radiolabelled HBV with hepatocytes over-expressing the C-terminal mutant of P and repeat the rest of the experiment as in "1".
3. Incubating radiolabelled HBV with hepatocytes over-expressing the N-terminal mutant of P and repeat the rest of the experiment as in "1".
4. Using wild type P as well as C-terrain mutant of P and their individual over-expression in a heterologous

Answer (4)

82. The cell membrane of neuron maintains intracellular conditions that differ from those of the extracellular environment. Such difference in intra-and extracellular conditions are critical to the function of the never cell as the nerve cell membrane resembles a charged capacitor. Assuming the electric field (F) across a parallel-plate capacitor is uniform and if membrane thickness is 7 nm and potential difference across the membrane is –60 mV, calculate E of the membrane.

1. $6 \times 10^5 \, V m^{-1}$
2. $7 \times 10^5 \, V m^{-1}$
3. $8.6 \times 10^6 \, V m^{-1}$
4. $6.6 \times 10^6 \, V m^{-1}$

Answer (3)

83. E. coli DNA ligase catalyses formation of a phosphodiester bond between the adjoining 3' hydroxyl, and the 5' phosphoryl ends in DNA duplexes. The energetic need for this reaction is met by the hydrolysis of NAD^+ to NMN^+ and AMP in a three-step reaction.

Following statements are bing made about the mechanism of this reaction.

(i) AMP is linked to the 5' phosphoryl end of the nicked DNA.
(ii) Adeylyl group of NAD+ is transferred to the ε-amino group of Lys in DNA ligase to form a phosphoamide adduct.
(iii) DNA ligase catalyses the formation of a phosphodiester bond by the nucleophilic attack of the 3' hydroxyl group onto the phosphate and releases AMP.

Based on the statements made above identify the correct sequence of the reaction steps.

1. (i)–(ii)–(iii)
2. (i)–(iii)–(ii)
3. (ii)–(i)–(iii)
4. (iii)–(i)–(ii)

Answer (3)

84. Given below are the types of vaccination (column A), the diseases or conditions against which the vacciration types are used (column B) and the advantages or disadvantages for using the vaccination types (column C)

A

a) Live attenuated
b) Inactivated or killed
c) Inactivated exotoxin

B

(i) Rabies
(ii) Measles
(iii) Diptheria

C

(x) Strong immune response; often life-long immunity with a few doses
(y) Stable immune response; cold chain is not required
(z) Chance of untoward immunological reactions are very low; less successful in inducing long-term immunity; need to be administered repeatedly

Which one of the following combinations is the most appropriate match?

1. a–i–z, b–ii-y, c–iii–x
2. a–ii–x, b–i–y, c–iii–z

3. a–iii–y, b–ii–x, c–i–z
4. a–ii–z, b–iii–x, c–i–y

Answer (2)

85. Actinomycin D inhibits the process of transcription in both prokaryotic and eukaryotic organisms. The following statements are made about actinomycin D–mediated inhibition of transcription :
   A. Actinomycin D inhibits transcription from a double stranded DNA template by either E. coli or yeast RNA polymerases.
   B. Actinomycin D inhibits transcription from a single stranded RNA template by eukaryotic viral RNA polymerases.
   C. Actinomycin D inhibits trasncription from single stranded ϕx174 DNa template by E. coli RNa polymerase immediately after viral DNA entry.
   D. Actinomycin D inhibits transcription from double stranded RNA template by eukaryotic RNA polymerase II.

   Which of the combinations of the above statements is a true representation of the mechanism of actinomycin D mediated inhibition.
   1. A only 2. A, B and C
   3. A, B and D 4. A and D only

   Answer (1)

86. During maturation process of some RNA molecules, formation of a 2'–5' phosphodiester bond takes place. Following statements are made about this phenomenon.
   A. Spliceosome mediated removal of intronic sequences occurs through the formation of a 2'–5' phosphodiester bond.
   B. Removal of group II introns occurs through the formation of 2'–5' phosphodiester bond.
   C. Enzymatic removal of introns from the yeast tRNA precursors involves 2'–5' phosphodiester bond formation.
   D. RNaseP mediated 5'-end maturation of tRNA precursors involves formation of a 2'–5' phosphodiester bond.

   Which one of the following combinations of the statements is a true representation?
   1. A only 2. A and D
   3. A and B 4. C and D

   Answer (4)

87. A plasmid with a linking number (Lk) of 200, topological winding (Tw) number of 200 and a writhing number (Wr) of 0 was transformed into E. coli. The plasmid was re-isolated from the culture of the trasnsformant. The re-isolated plasmid was found to possess the same molecular weight as the original plasmid, but it possessed a writing number of –5. Following statements are made about this observation.
   A. Lk of the re-isolated plasmid would be 195.
   B. Lk of the re-isolated plasmid would remain 200.
   C. Tw of the re-isolated plasmid would remain 200.
   D. Tw of the re-isolated plasmid would be 195.

   Which one of the following combinations of the above statements is the correct represent-tation fo the facts.
   1. A only 2. A and C
   3. A and D 4. D only

   Answer (4)

88. Following statemnts are being made about the orientation of the N-glycosidic bond between the base and the sugar in the following DNA duplexes.
   A. 'anti' for B form DNA duplexes
   B. 'syn' for B form DNA duplexes
   C. 'anti' for A form DNA duplexes
   D. 'syn' for A form DNA duplexes

   Which one of the following combinations of the above statements is correct?
   1. A and C 2. B and C
   3. A and D 4. B and D

   Answer (1)

89.
   1. Class I release factors decode the stop codons while the RF3 is a GTPase that stimulates recyeling of the class I release factors.
   2. Free RF3 has a higher affinity for GTP than GDP
   3. RF1 and RF2 share a conserved segment of 'GGQ' sequence which is essential for the polypeptide release.
   4. RF1 and RF2, individually possess another stretch of tripeptide sequences which are involved in the recognition of the termination codons.

   Answer (2)

90. G protein-coupled receptors (GPCRs) are used to detect and respond to many different types of signals, including neurotransmitters, hormones involved in glycogen and fat metabolism and even photons of light.

   Which one of the following statements regarding GPCR is INCORRECT?
   1. GPCRs are a large family with a common structure of seven membrane spanning α helices.
   2. GPCRs are coupled to trimeric G proteins comprising three subunits α, βnd . γ
   3. The Gα subunit is a GTPase switch protein that alternates between an active ('on') state with bound GTP and an inactive ('off') state with GDP.
   4. The 'on' form gets bound to β and γsubunits and activates a membrane-bound effector like adenylyl cyclase, phospholipase C or ion channel.

   Answer (4)

91.

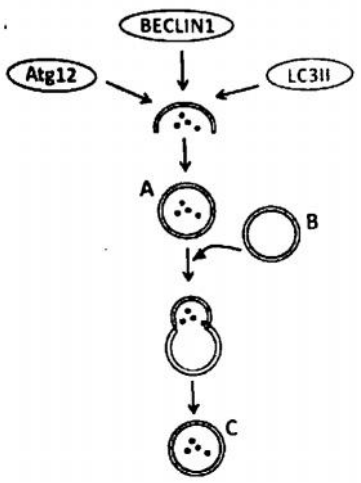

The following intracellular event occurs in a cell that is subjected to conditions of starvation.

Which one of the following statements correctly represents the event shown above?

1. The cell is undergoing apoptotic cell death with the help of lysosomes (A).
2. The cell is undergoing autophagy by formation of autophagolysosomes (C).
3. The cell is undergoing necroptosis.
4. The cell is undergoing sutophagy and fusion occurs between lysosome (B) and autoph-agolysosome (A).

Answer (2)

92. The extracellular matrix (ECM) is a complex combination of secreted proteins that is involved in holding cells and tissues together. The components of ECM form a network by binding to each other and communicate with cells by binding to adhesion receptors on the cell surface. ECM comprises mainly two classes of macromolecules, proteoglycans and very high molecular weight large proteins.

Which one of the following statements regard-ing ECM constituents is INCORRECT?

1. Proteoglycans are a subset of secreted or cell surface-attached glycoproteins containing covalently linked specialized polysaccharide chains called glycosaminoglycans (GAGs).
2. GAGs are long branched polymers of specific repeating disaccharides of sialic acid and glucose or galactose.
3. Major types of GAGs present in ECM are heparan sulphate, chondroitin sulphate, dermatan sulphate, keratan sulphate and hyaluronan.
4. Major types of large proteins present in ECM are collagen, laminin, elastin and fibronectin.

Answer (2)

93. Present-day cancer treatment uses many approaches. Beyond surgery and radiation treatment, which are most often employed in cases of larger, more discrete tumors, drug therapies can be used to target residual tumor cells and to attack dispersed cancers. Chemotherapies by anti-cancer drugs are mostly aimed at blocking DNA synthesis and cell division.

A list of anti-cancer drugs is given in column A, their chemical nature in column B and their mechanism of action in column C.

A

i) Methotrexate
ii) Etoposide
iii) 5-fluorouracil
iv) Paclitaxel

B

a) Podophyllotoxin
b) Pyrimidine analogue
c) Alkaloid
d) Folic acid analogue

C

I Inhibits fromation of tetrahydrofolate
II Inhibits thymidylate synthase
III Interferes with break down of microtubules required for cell division
IV Forms stable complex with DNA and topoisomerase II affecting re-ligation of DNa strands

Which one of the following is the most appropriate match?

1. i-a-I, ii-b-II, iii-c-III, iv-d-IV
2. i-b-II, ii-a-III, iii-d-I, iv-c-IV
3. i-c-III, ii-d-IV, iii-a-II, iv-b-I
4. i-d-I, ii-a-IV, iii-b-II, iv-c-III

Answer (4)

94.

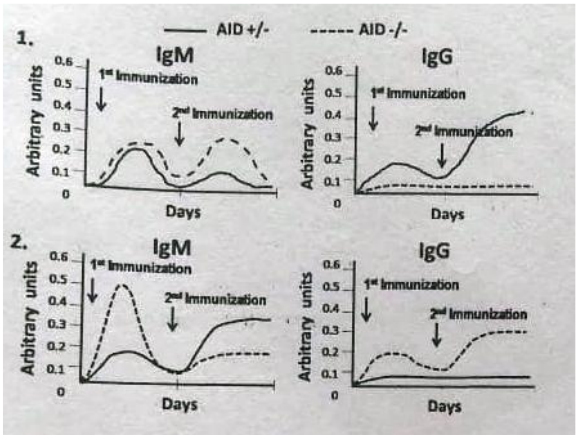

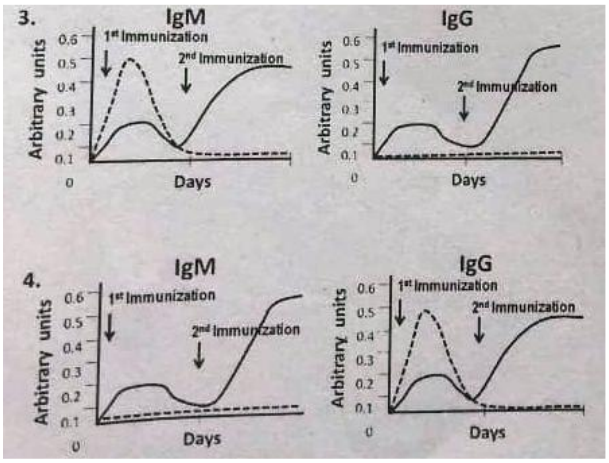

Activation-induced cytidine deaminase (AId) is the key mediator of somatic hypermutation, gene conversion and class-switch recombination. In order to ascertain the role of AID in class-switch recombination, immune response against a target antigen was compared between AID knock-out mice (AID-/-) with that of mice retaining a functional copy of the AID gene (AID+/–). Development of IgM and IgG antibodies against the target antigen was then measured following successive immunization and plotted graphically.

Which one of the following is the most appropriate representation of the experiment?

Answer (1)

95. Following statements were made regarding vulval development in Caenorhabditis elegans:
   A. The six vulval precursor cells (VPCs) are influcenced by the anchor cell to form an equivalence group.
   B. In the loss of function lin-12 mutants, both cells become uterine whereas in gain of function mutants, both become anchor cell.
   C. If the anchor cell is destoyed early in development, all the six VPCs divide once and contribute towards the formation of hypodermal cells.
   D. The anchor cell/ventral uterine precursor decision is due to Notch-Delta mediated mechanism of restricting adjacent cell fates.
   E. The paracrine factor secreted by the anchor cell directly activates the Notch-delta pathway.

   Which one of the following options represents a combination of correct statements?
   1. A, C and D 2. A, B and D
   3. C, D and E 4. B, D and E

Answer (3)

96. Change in leaf morphology is observed during transition from vegetative to reproductive phase in several plants. The following statements are proposed to explain the above observation :
   A. Alteration in the gene content of leaves of reproductive phase from those of vegetative phase.
   B. Differential methylation pattern of genes influencing leaf development and morphology.
   C. Mutation in transcription factor that prevents its association with promoter elements of genes regulating leaf development.
   D. Small RNA mediated inhibition of gene expression of a homeotic gene.

   Which one of the following options represents a correct combination of statements that could explain the observed changes?
   1. B and C 2. A and D
   3. B and D 4. A and C

Answer (3)

97. cAMP signalling plays a very important role in the development of *Dictyostelium discoideum*. Below are few statements related to it.
   A. Every amoeba at the time of aggregation has the potential to make, receive and relay cAMP.
   B. *acb*$^-$ mutants develop normally but the spores formed appear glassy and are unable to germinate.
   C. The spores formed by the *acg*$^-$ mutants germinate in the sorus itself.
   D. RegA is an extracellular phosphordiesterase.
   E. cAMP is continuously secreted in nanomolar amounts during aggregation.

   Which combination of the above statements is correct?
   1. A and D 2. A and B
   3. A and E 4. B and D

Answer (3)

98. Torpedo, is known to serve as a receptor for Gurken. Deficiencies of the torpedo gene in *Drosophila* cause ventralization of the embryo. In an experiment. the germ cell precursors from a wild type embryo were transplanted into embryos whose mother carried the *torpedo* mutation. Also, the reverse experiment, i.e., transplantation of germ cell precursors from torpedo mutants into wild type embryos was done. Thetorpedo deficient germ cells developed In a wild type female showed normal dorso-ventral axis, while the wild type germ cells developed in a *torpedo* deficient female showed ventralized egg.
   Some of the following statements are drawn from the above experiments and some from known facts to understand the functioning of Torpedo.
   A. Zygotic contribution of Torpedo is essential for the development of dorsoventral axis.
   B. Maternal contribution of Torpedo is essential for the development of dorsoaventral axis.
   C. Since Torpedo is a receptor for Gurken and follicle cells surround the part of the oocyte where Gurken is expressed, it is likely that Torpedo is expressed in follicle cells.
   D. Gurken signalling initially dorsalizes the follicle cells, which in turn send signal to organize the dorso-ventral polarity in oocyte.
   E. Gurken signalling initially dorsalizes the nurse cells which help in generation of dorso-ventral polarity in oocyte.

   Which one of the following combination of statements is most appropriate?
   1. B, C and D 2. A, C and D
   3. B, C and E 4. A, D and E

Answer (1)

99. Given below arc few statements regarding the role of Disheveled (Dsh) and β-catenin (βcat) in the development of sea urchin.

A. Dsh is localized in the vegetal cortex of the oocyte before fertilization and in the region of the 16-cell embryo about to become the micromeres.
B. Dsh is localized in the cytosol of the oocyte during, oogcnesis and in the micromere forming blastomeres of a 16-cell embryo.
C. β-cat accumulates predominantly in the microrneres and somewhat in the veg, tier cells.
D. Treatment of embryos with lithium chloride does not allow the accumula-tion β-cat in the nuclei of all blastula cells, and the animal cells thus become specified as endoderm and mesoderm.
E. When 13-cat is prevented from entering the nucleus, the embryo develops as a ciliated ectodermal ball.

Which one of the following options represents a combination of correct statements?

1. B, C and E 2. A. C and D
3. A, C and E 4. B D and E

Answer (2)

100. Which one of the following statements regarding limb regeneration in salamander is correct?
1. A normal limb is regenerated after amputation, irrespective of whether the cut was made below the elbow or through the humerus.
2. It occurs by compensatory regeneration and does not include formation of an apical ectodermal cap.
3. Regeneration occurs through formation of a blastema, which essentially consists of unspecified multipotential progenitor cells.
4. Proliferation of the blastema cells does not require nerves or factors secreted by the nerves.

Answer (3)

101. To characterize the mechanism/s by which heat-stress is perceived in Arabidopsis, a team of researchers fused a Heat Shock promoter with luciferase gene. Transgenic plants having promoter:luciferase fusion were raised. Such plants revealed strong luciferase expression upon heat-stress but they showed no expression under unstressed control condition. Subsequently, these transgenic plants were mutagenized by EMS and seeds from F_2 generation were obtained. To analyze the downstream positive regulators of heart-stress, the researchers should analyze seedlings that are
1. expressing luciferase in the presence of heat-stress
2. not expressing luciferase in the presence of heat-stress
3. expressing luciferase in the absence of heat-stress
4. not expressing luciferase in the absence of heat-stress

Answer (2)

102. Two near inbred parental lines P1 and P2 of an angiosperm species are crossed to produce F_1 seeds in which, the ploidy of the endosperm is 6N. If plants generated from these F_1 seeds are backcrossed with P1, what will be the ploidy of the somatic cells in the next generation?

1. 2N 2. 4N
3. 5N 4. 6N

Answer (2)

103. The table given below represents the types of intercellular transport in "Column I" in land plants and their transport pathways in "Column II".

	I		II
A.	Apoplastic	i.	Via interconnecting plasmodesmata.
B.	Symplastic	ii.	Via the water filled spaces of the cell wall materices and lumen of xylem tracheary elements.
C.	Transcellular transport	iii.	Via the vacuole across the tonoplast followed by exit across the plasma membrane before regaining entry to the adjacent cell through the plasma membrane.

Which one of the following combinations matches column I correctly with column II

1. A–i, B–ii, C–ii 2. A–ii, B–i, C–iii
3. A–iii, B–ii, C–i 4. A–i, B–iii, C–ii

Answer (2)

104.

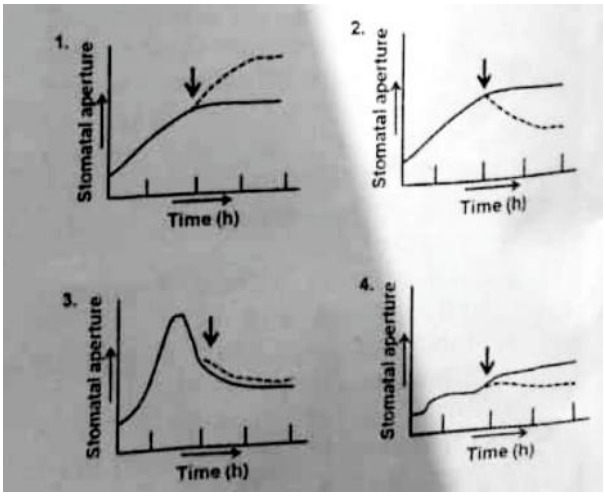

Stomata from detached epidermis of dayflower (*Common communis*) were treated with saturating of red light. In a parallel treatement, stomata treated with red light were also illuminated with blue light (indicated by arrow). From the graphs shown below, select the correct pattern of stomata opening (solid lines and dotted lines represent stomatal aperture under red and blue lights, respectively).

Answer (1)

105. Following are certain statements regarding Rubisco, the predominant protein in plant leaves that catalyzes the initial reaction of the Calvin-Benson cycle.
   A. During the oxygenase activity of Rubisco 02 is used as substrate to produce three-carbon molecule, 3-phosphoglycerate and two-carbon molecule, 2-phosphoglycolate.
   B. In red and brown algae, the large subunit - of Rubisco is localized in the chloroplast while small subunit is localized in the nucleus.
   C. The bound sugar phosphates in Rubisco are specifically removed by an ATP dependent enzyme, Rubisco activase.
   D. The active form of Rubisco catalyzes carboxylation or oxygenation reactions in live steps. Which one of the following combinations of above statements is correct?
   1. A, B and C 2. A, B and D
   3. B, C and D 4. A, C and D

Answer (4)

106. Given below are certain statements regarding plant-pathogen interactions:
   A. The pattern recognition receptor (PRR), upon perceiving pathogen or microbe-associated patterns (PAPMs/MAMPs), activates plant defenses resulting in pattern triggered immunity (PTT).
   B. AvrPto is a resistance gene in tomato that acts against pathogenic attack by the bacterium *Pseudomonas syringae* pv. tomato.
   C. The effector molecules produced by pathogen is recognized by resistance (R) gene present in plants resulting into a defense strategy known as effector triggered immunity (ETI).
   D. Defense mechanisms triggered in plants during PTI are usually stronger than those during ETI.

   Which one of the following combinations above statements is correct?
   1. A and B 2. C and D
   3. A and C 4. B and D

Answer (*)

107. A chemist synthesizes three new chemical compounds in the laboratory and names them as X, Y and Z. After analysing mutagenic potential of all these compounds, the geneticist observed that all are highly mutagenic. The geneticist also tested the potential of mutations induced by these compounds to be reversed by other known mutagens and obtained the following results.

Mutations produced by	Reversed by		
	Nitrous acid	Hydroxy-lamine	Acridine orange
X	Yes	some	No
Y	No	No	No
Z	No	No	Yes

Assuming that X, Y and Z caused any of the three types of mutations, transition, transversion or single base deletion, what

Answer (2)

108.

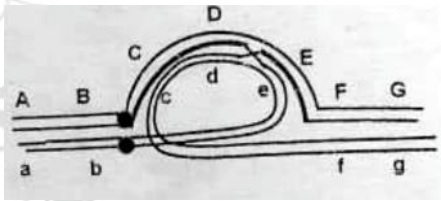

An individual is having an inversion in heterozygous condition. The regions on normal chromosome are marked as A,B,C,D,E,F,G while the chromosome having inversion has the regions as a,b,e,d,c,f,g. The diagram given below shows pairing of these two homologuous chromosomes during meiosis and the site of a crossing over is indicated:

The following statements are given to describe the inversion and the consequence of crossing over shown in the above diagram:
   A. This is a pericentric inversion
   B. This will generate a dicentric and an acentric chromosome following separation of chromosomes after crossing over
   C. This will generate two monocentric recombinant chromosomes following separation of chromosomes after crossing over
   D. All the gametes thus formed will have deletion and/or duplication and will be non-viable
   E. 50% of the gametes having recombinant chromatid will be non-viable, while 50% gametes having non-recombinant chromatid will survive
   F. This is a paracentric Inversion

   Which combination of the above statements describe the inversion and meiotic consequences correctly?
   1. A, B and C 2. A,C and E
   3. B, E and F 4. C, D and F

Answer (3)

109.

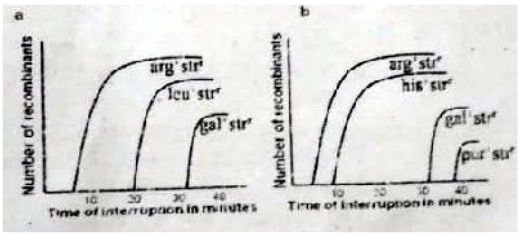

Two Hfr strains, Hfr–1 (arg^+ leu^+ gal^+ str^r) and Hfr–2 (arg+ his+ gal+ purr strr) were mated with a F– strain (arg– leu– gal– his+ purs strr). The results of the interrupted matin experiment are shown as plots 'a' and 'b', respectively.

Based on these results, identify which of the options accurately reflects the order of

1. 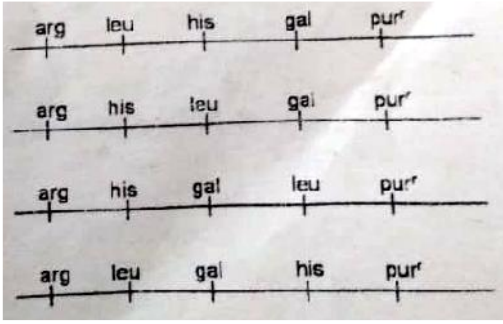

Answer (2)

110. The Cl content or red blood cells (RBCs) in the venous blood was found to be higher than that in arterial blood in a human subject. Following proposals were made to explain these observations:
   A. The high pCO_2 in venous plasma leads to increased diffusion of CO_2 into RBC and the formation of H_2CO_3.
   B. HCO_3- content in the RBC of venous blood becomes much greater than that in plasma.
   C. The excess HCO_3^- leaves the RBC of venous blood alongwith Na+ to plasma by a Na+ – HCO_3^- symporter.
   D. The increased Na+ in the venous plasma is transported to the RBC along with Cl^- Select the combination with INCORRECT statements from the following options.
   1. A and B 2. B and C
   3. A and D 4. C and D

Answer (2)

111.

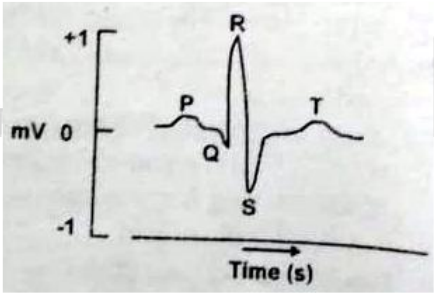

The different waves of normal electrocardiogram (ECG) of a human subject are shown below:

The relationship of the events of cardiac cycle to these ECG waves are proposed in the following statements:
   A. The P wave occurs due to the depolarization of atria
   B. The atrial repolarization is responsible for the T wave
   C. The QRS complex occurs during ventricular depolarization
   D. Q–T interval indicates plateau portion of auricular action potential

Select the combination with INCORRECT statements from the following options :
   1. A and B 2. B and C
   3. C and D 4. B and D

Answer (4)

112. The excitation of auditory hair cells by the displacement of stereocilia has been explained in the following proposed statements:
   A. The gradual increased height of stereocilia is required for the transduction process.
   B. The changes of membrane potential of auditory hair cells are proportional to the direction and magnitude of the displacement of stereocilia.
   C. The higher concentration of K+ in endolymph and higher concentration of Na+ in perilymph are not required for the excitation of hair cells.
   D. The mechanically sensitive cation channels on the top of stereocilia are not adapted to maintain displacement of stereocilia.

Select the combination with INCORRECT statements from the following options :
   1. A and B 2. B and C
   3. C and D 4. A and C

Answer (3)

113. The peaks of the compound action potential (i.e., A, B and C) recorded from a mammalian mixed nerve were affected after application of increasing pressure on the nerve. Some probable changes of compound action are stated below:
   A. 'A' peak was inhibited by lower intensity of pressure
   B. 'C' peak was inhibited by higher intensity of pressure
   C. 'B' peak was inhibited by lower intensity of pressure
   D. 'C' peak was inhibited by lower intensity of pressure
   E. 'A' peak was inhibited by higher intensity of pressure

Select the option with the combination of CORRECT statements.
   1. A and B 2. B and C
   3. C and D 4. D and E

Answer (1)

114. The different segments of renal tubule (column A) and the mechanism of Na+ transport in the apical memberane of tubular cells (column B) are tabulated below:

	Column A		Column B
(a)	Proximal tubule	(i)	$Na^+ – Cl^-$ symporter
(b)	Thick ascending loop of Henle	(ii)	Diffusion through Na^+-selective channel (ENaC)
(c)	Early distal tubule	(iii)	Na+ – glucose symporter
(d)	Late distal tubule and collecting duct	(iv)	$1 Na^+ – 1 K^+ – 2 C1^-$ Symporter

Select the option with the correct matches:

1. a–(iii), b–(iv), c–(i), d–(ii)
2. a–(iv), b–(iii), c–(ii), d–(i)
3. a–(i), b–(ii), c–(iii), d–(iv)
4. a–(ii), b–(i), c–(iv), d–(iii)

Answer (1)

115.

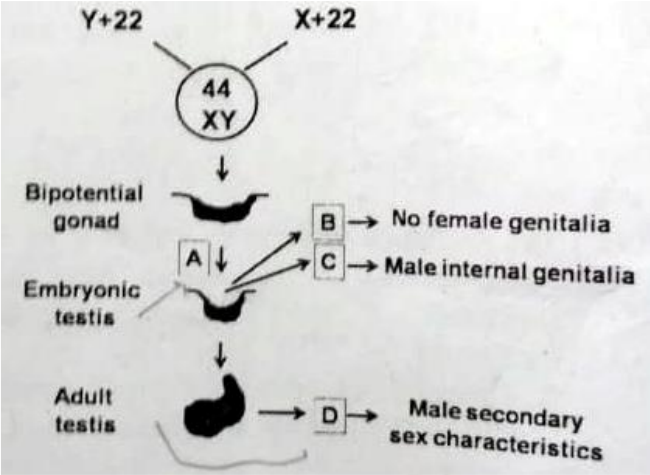

The figure below represents normal sex determination, differentiation and development in humans.

Identify A, B, C and D.

1. A = WTI (Wilm's Tumor 1), B = MIS (Mullerian Inhibitory Substance), C = SRY, D = Testosterone
2. A = GnRH, B = FSH, C = Testosterone, D = 5α Reductase
3. A = SRY, B = MIS, C = Testosterone, D = DHT (Dihydrotestosterone)
4. A = WTI, B = LH, C = ABP (Androgen Binding Protein), D = Inhibin

Answer (3)

116. A virgin Drosophila female was crossed with a wild type male. The F1 progeny obtained had four types of males as shown below.

Phenotype	White eyed	Wild type	Cross veinless	White eyed and crossveinless
Number	50	3	44	3

Assuming that white eye and crossveinless mutations are X-linked and recessive, the following statements were made:

A. F_1 females were also of four types as that of males.
B. The white eyed crossveinless male flies appeared due to independent assortment
C. The map distance between the genes for white eye and crossveinless is estimated to be 12 cM.
D. The map distance between white eye and crossveinless is estimated to be 6 cM.
E. All F_1 females are expected to be wild type.
F. The F_1 wild type males appeared due to crossing over.

The combination with correct statements is :

1. C, E, F
2. A, B, D
3. A, D, F
4. B, D, E

Answer (3)

117.

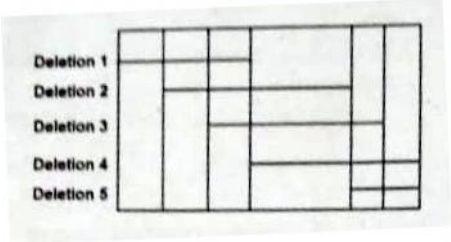

The locations of five overlapping deletions have been mapped to a Drosophila chromosome as shown below

(Horizontal lines in the above figure indicate the deleted regions)

Recessive mutations a, b, c, d and e are known to be located within this region, but the order of mutations on the chromosome is not known. When the flies homozygous for the recessive mutations are crossed with flies homozygous for the deletions, the following results are obtained (letter "m" represents mutant phenotype and "+" represents the wild type).

Deletion	Mutation				
	a	b	c	d	e
1	+	m	m	m	+
2	+	+	m	m	+
3	+	+	+	m	m
4	m	+	+	+	m
5	m	+	+	+	m

On the basis of the above data, the relative order of the five mutant genes on the chromosome is

1. b c d e a
2. a b c d e
3. b c e a d
4. c d b e a

Answer (1)

118.

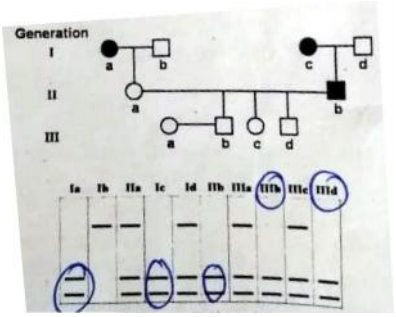

The pedigree given below follows the inheritance pattern of a late-onser (after age of 30 years) genetic disease that is 100% penetrant. Affected individuals are indicated by a solid circle (woman) or solid square (males). RFLP analysis of DNA from each individual is shown below in the pedigree.

Which grandchildren (IIIb to IIId) will be affected by the disease after attaining the age of 30 years?

1. Only IIIb
2. Both IIIb and IIIc

3. Both IIIc and IIId 4. Both IIIb and IIId

Answer (4)

119. Following table contains some of the generalizations of evolutionary biology :

	Column I		Column II
A	Cope's Rule	(i)	Population lineages tend to increase in body size over evolutionary time.
B.	Dollo's Law	(ii)	There is constant probability of extinction in family of related organisms.
C.	Ockham's Principle	(iii)	Complex characters, once lost, are not regained.
D.	Van Valen's Law	(iv)	Accept the simplest theory that works

Which of the following is correct match between Column I and II?

1. A–(i), B–(ii), C–(iv), D – (iii)
2. A–(i), B–(iii), C–(iv), D–(ii)
3. A–(ii), B–(iii), C–(i), D–(iv)
4. A–(iv), B–(iii), C–(i), D–(ii)

Answer (2)

120.

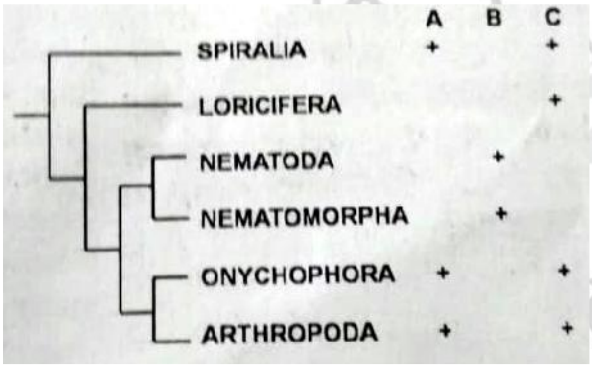

Three anatomical characteristics (A, B and C) of invertebrate nervous system are used to build a generalized cladogram given below. Presence of the anatomical character is indicated by '+'

Based on the pattern of character distribution, pick the correct combination that are represented by A, B and C

1. A-unraired nerve cord, B-paired nerve cord. C-cephalic ganglia
2. A-cephalic ganglia, B-unpaired nerve cord, C-paired nerve cord
3. A-cephalic ganglia, B-paired nerve cord, C-unpaired nerve cord.
4. A-unpaired nerve cord, B-cephalic ganglia, C-paired nerve cord

Answer (2)

121. In order to survive in a non-aquatic environment, plants acquired serveral adaptations with specialized functions. Given below is a list of features/characteristies (Column A) and their potential role (Column B).

	Column A		Column B
A.	Waxy cuticle	(i)	Mechanical support
B.	Thickened or lignified cell walls	(ii)	Protection against excess light
C.	Homolohydry	(iii)	Restrict water loss
D.	Pigmentation	(iv)	Vascular system

Which one of the following options represents & correct match between the adaptations and their functions?

1. A–(iv), B–(ii), C–(i), D–(iii)
2. A–(iii), B–(i), C–(iv), D–(ii)
3. A–(ii), B–(iii), C–(ii), D–(i)
4. A–(i), B–(iv), C–(iii), D–(iv)

Answer (2)

122. Following table presents bryophyte phyla with their selected characteristics.

Characters	Phylum		
	A	B	C
Gametophyte cells with numerous chloroplasts	+	+	–
Gametophyte with multicellular rhizoid	+	–	–
Sporophyte body with stomata	+	–	+

+ Present; – Absent

In the above table, phyla A, B and C represent

1. A – Marchantiophyta, B – Bryophyta, C–Anthocerotophyta
2. A – Bryophyta, B – Marchantiophyta, C–Anthocerotophyta
3. A–Anthocerotophyta, B–Marchantiophyta, C–Bryophyta
4. A – Bryophyta, B – Anthocerotophyta, C–Marchantiophyta

Answer (2)

123. Following table shows a list of clades and plants:

	Clades		Plants
A.	Basal angiosperms	(i)	Black pepper
B.	Magnolids	(ii)	Orchid
C.	Monocots	(iii)	Star anise
D.	Eudicots	(iv)	Strawberry

Which one of the following is a correct match for the above?

1. A–(iii), B-(iv), C-(ii), D-(i)
2. A-(ii), B-(i), C-(iii), D-(iv)
3. A-(ii), B-(iv), C-(iii), D-(i)
4. A-(iii), B-(i), C-(ii), D-(iv)

Answer (2)

124. The following table shows names of bones (Column A) and specific features (Column B)

	Column A		Column B
A.	Axis vertebra	i.	Deltoid ridge
B.	Humerus	ii.	Aeromion process
C.	Ulna	iii.	Odontoid process

D. Pectoral girdle iv. Sigmoid notch

Which one of the following options gives the correct match of the bones with their specific features?

1. A–iii; B–i; C–iv; D–ii
2. A–ii; B–i; C–iii; D–iv
3. A–iv; B–ii; C–i; D–iii
4. A–i; B–iii; C–iv; D–ii

Answer (1)

125.

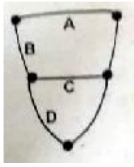

The figure below shows the nervous system of Mollusca with ganglia and the connecting nerves. The connecting nerves are labelled as A, B, C and D.

Which one of the following options has correct labelling of A, B, C and D?

I. A-Cerebral commissure; B-Lert Cerebropedal connective; C-Pedal commissure; D-Left Pedal-visceral connective
2. A-Cerebral connective; B-Left Cerebro-pedal commissure; C-Pedal connective; D-Left Pedal-visceral commissure
3. A-Occipital commissure; B-Occipito-pedal connective; C-Pedal commissure; D-Left Pedo-caudal connective
4. A-Cerebral connective; B-Left Cerebro-pedal commissure; C-Pedal comntissure; D-Pedal-caudal connective

Answer (1)

126. Following are certain statements regarding energy efficiencies of ectotherms and endotherms

A. Ectotherms have high assimilation efficiency but low production efficiency.
B. Ectotherms have low assimilation efficiency but high production efficiency.
C. Endotherms have high assimilation efficiency but low production efficiency.
D. Endotherms have low assimilation efficiency but high production efficiency.

Which one of the following represents the combination of correct statements?

1. A and B 2. B and C
3. C and D 4. A and C

Answer (2)

127. Given below are some properties related to botanical and zoological nomenclature.

A. Absence of tautonyms
B. Presence of genus and species ranks only
C. Absence of principle of coordination
D. Presence of only holotype and neotype Select the correct combination that distinguishes botanical nomenclature from zoological nomenclature system.

1. A, 13 and D 2. A, 13 and C
3. A and C only 4. A, C and D

Answer (3)

128. Following table gives a list of international environmental agreements and areas covered.

	Agreement		**Area covered**
A.	Basel Convention	(i)	Biosafety
B.	Cartagena protocol	(ii)	Control of transboundary movement of hazardous wastes and their disposal
C.	Kyoto protocol	(iii)	Greenhouse gas emission reductions
D.	Stockholm convention	(iv)	Persistent organic pollutants

Which of the following is correct combination?

1. A-(i), B-(ii), C-(iv), D-(iii)
2. A-(ii), B-(i), C-(iii), D-(iv)
3. A-(iv), B-(i), C-(iii), D-(ii)
4. A-(ii), B-(iv), C-(iii), D-(i)

Answer (2)

129.

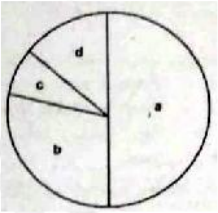

The following figure is a "risk-graph" that illustrates the percent risk a species faces towards extinction.

The following are ranks assigned according to IUCN's red-list category:

(i) Critically endangered
(ii) Near threatened
(iii) Vulnerable
(iv) Least concern

Which one of the following is the most appropriate match between the percent-risk and their assigned rank?

1. a - b - (iii), c — (iv), d — (ii)
2. a — (i), b — (iv), c — (iii), d — (ii)
3. a —(iii), b — (ii), c — (i), d — (iv)
4. a— (iv), b — (iii), c — (ii), d — (i)

Answer (4)

130. The complexity of a food web in a community is quantified using certain parameters which are defined below. Which of the following is an INCORRECT representation?

1. Chain length = $\frac{\text{Average number of links between trophic levels}}{\text{Total number of trophic levels}}$

2. Connectance = $\frac{\text{actual number of links in a food web}}{\text{potential number of links in a food web}}$

3. Potential links in a food web where 'n' species are present $= \frac{n(n-1)}{\text{actual number of links}}$

4. Linkage density $= \frac{\text{actual number of links in a food web}}{\text{Number of species in a food web}}$

Answer (*)

131.

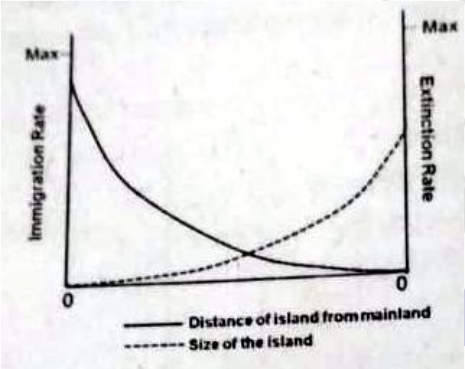

The above graph illustrates two lines that represent the immigration and extinction rates for an island based on its distance from mainland (solid line) and its size (dotted line). Which of the following is true for this island?

1. It is close to the mainland and is very small.
2. It is far from mainland and is very large.
3. It is close to the mainland and is very large.
4. It is far from the mainland and is very small.

Answer (3)

132. Inclusive fitness of an animal can be measured as a sum of direct fitness and indirect fitness. Imagine you have 10 offsprings. Through diligent parental care, 5 survive to reproduce. You give your life in a heroic deed to save a total of 5 of your nieces and nephews. What is your inclusive fitness?

1. 15 2. 12.5
3. 7.5 4. 3.75

Answer (4)

133. Altruism describes a behaviour performed by animals that may he disadvantageous to self while benefitting others. Which one of the following statements is INCORRECT about altruism?

1. It is the net gain of direct fitness when sociality is facultative.
2. It is under positive selection via indirect fitness benefits that exceed direct fitness costs.
3. It generates indirect benefit by enhancing survivorship of kin.
4. It is favoured when rb – c > 0 where c is fitness cost to altruist, b is fitness benefit to recipient, and r is genetic relatedness.

Answer (1)

134. Given are some statements with reference to the use of genes in plant molecular systematics.

A. mtDNA are not preferred over cpDNA or rDNA because they generally show slow rate of sequence evolution and fast rate of structural evolution.
B. cpDNA are not preferred because of their haploidy, uniparental inheritance, and absence of recombination among cpUNA molecules.
C. rDNA such as ITS are preferred for their higher evolutionary rates as well as shorter sequence length.
D. rDNA and cpDNA cannot be used 9' simultaneously in molecular systematics since they represent conflicting patterns of inheritance.

Which of the above statements are INCORRECT?

1. A, C and D 2. A, B and C
3. A and C only 4. B and D only

Answer (*)

135. Following are key points about the effect of genetic drift:

A. Genetic drift is significant in small populations
B. Genetic drift can cause allele frequencies to change in a pre-directed way
C. Genetic drift can lead to a loss of genetic variation withing populations.
D. Genetic drift can cause harmful alleles to become fixed.

Which one of the following combination of the above statements are true?

1. A and B only 2. A and C only
3. A. B and C 4. A. C and D

Answer (4)

136. In order to visualize the intracellular organization of a cell, one can utilize various microscopy-based techniques. These include;

A. Differential interference contrast (DIC) microscopy
B. Phase constrast microscopy
C. Dark field microscopy
D. Epifluorescence microscopy
E. Scanning electron microscopy
F. Transmission electron microscopy
G. Confocal microscopy

Which of the above mentioned microscopes can be used to study the intracellular dynamics using live cell imaging?

1. A, B, E, F, G 2. A, B, C, D, G
3. A, D, E, F, G 4. C, D, E, F, G

Answer (2)

137. A certain protein has been assumed to pia) an indispensable role in the survival of an intracellular parasite inside the host cells. Which one of the following techniques will best prove the assumption to be correct?

1. Treat the parasite-infected host cells with an

inhibitor of the protein and check the number of parasites per host cell under the microscope.
2. Check the expression of the protein in parasite-infected host cells.
3. Cheek the activity of the protein in parasite-infected host cells.
4. Treat the parasite-infected host cells with an activator of the protein and check the number of parasites per host cell under the microscope.

Answer (*)

138. Given below is a table with information on isotopes, their half life and type of particle(s) they emit.

Symbol and atomic weight		Half life		Type of particle(s) emitted	
(a)	^{11}C	(i)	5700 yrs	(x)	β
(b)	^{14}C	(ii)	15.1 hours	(y)	γ
(c)	^{24}Na	(iii)	20 min		

Choose the correct combination from the options given below.
1. (a)–(iii)–(y); b–(ii)–(x), (y); (c)–(i)–(y)
2. (a)–(iii)–(x); b–(i)–(x); (c)–(ii)–(x), (y)
3. (a)–(ii)–(x), (y); b–(iii)–(x), (y); (c)–(i)–(x)
4. (a)–(i)–(x); b–(ii)–(x); (c)–(iii)–(x), (y)

Answer (1)

139. Which one of the following set of essential components are required for sanger method of DNA sequencing in a requird buffer containing MgCl2 and Tris-HCl?
1. DNA template, a primer, 4 deoxyribo-nucleotdes, DNA polymerase
2. DNA template, a primer, 4 labelled dideoxyribonucleotides, DNA polymerase, DNA ligase
3. DNA template, 4 deoxyribonucleotides, 4 labelled dideoxyribonucleotides, DNa polymerase, DNA ligase
4. DNA template, a primer, 4 labelled dideoxyribonucleotides, DNA polymerase, telomerase

Answer (1)

140. A 1257 bp genomic DNA sequence of a prokaryotic gene was cloned under a strong consititutive promoter along with a suitable poly A signal and used for sevelopment of transgenic tobacco plants. Molecular analysis revealed the presence of three types/lengths of transgene derived mRNAs: 555 bp, 981 bp and 1257 bp-in the leaves of transgenic plants. The following statements were proposed to explain the above results.
A. The three mRNAs represent alternatively spliced transcripts due to the presence of putative intronic sequence in the gene.
B. The gene sequence was characterited by the presence of potential polyadenylation signals that resulted in premature termination of transcription.
C. Expression of full-length transcripts (1257 bases) was lethal to the transfonued cells.
D. The transgenic plants were chimeric in nature and comprised of as mix of transformed and untrunsformed cells.

Which of the following combinations of the above statements would correctlyin the obtained results?
1. A and C 2. B and D
3. A and B 4. C and D

Answer (3)

141. In order to detect minor variations in antigen concentration, the following procedures were suggested. Which one will likely be the best option'?
1. Antigen coated microtitre well → add antibody→ add enzyme conjugated secondary antibody → add substrate and measure colour.
2. Antibody coated microtitre well → add antigen → add enzyme conjugated secondary antibody → add substrate and measure colour.
3. Preincubate antigen with fixed amount of antibody → add to antigen coated well ~~add~~ enzyme conjugated secondary antibody → add substrate and measure colour.
4. Preincubate antigen with fixed amount of antibody → add to antibody coated well ~~add~~ enzyme conjugated secondary antibody → add substrate and measure colour.

Answer (4)

142. Three students (P, Q. R) in a research lab were trying to identify proteins that interact with a transcription factor X. P performed gel filtration experiments and identified that X was found along with proteins A, B. C and D. Q performed co-immunoprecipitation experiments using antibodies to X and identified A. B and C. R did a yeast-2-hybrid screen and identified only B.

The following are likely conclusions that may explain all the results:
(i) A, B, C and D are in a complex with X.
(ii) X directly interacts with B.
(iii) Only A, B and C are in complex with X.
(iv) D is probably weakly associated with X.

Which of the above explains all the results?
1. (i), (ii) and (iii) 2. (i), (ii) and (iv)
3. (i), (iii) and (iv) 4. (ii), (iii) and (iv)

Answer (2)

143. Sub-cellular fractionation-based assays ha'e been used to identify carious organelles in the mammalian cells. In order to characterize such organdies in a living mammalian cell, which of the following microscopy-based method would be the

most accurate?

1. use of fluorescent probes specific for organelles.
2. use of organelle specific fluorescent probes followed by microinjection of fluorescent antibodies against organelle-specific protein.
3. use of fluorescent probes in permeabilized cells
4. use of organelle specific fluorescent probes followed by cryo-electron microscopy

Answer (2)

144. From the following statements.

A. Surface plasmon resonance can be used to determine binding constants only in the range of $10^2 - 10^3$ M.

B. *de novo* sequencing is not possible by mass spectral methods.

C. The position of hydrogen atoms in proteins is not directly determined by X-ray diffraction.

D. Circular dichroism and nuclear magnetic resonance spectroscopy do not give the same information on protein structure.

Choose the option with all correct statements.

1. A, B, C
2. A, C, D
3. B, D
4. C, D

Answer (4)

145. A recarcher attempted to clone two genes (X and Y) independently in a plasmid vector tor over expression and purification in *E. coli*. All attempts to clone gene X were unsuccessful whereas gene 'Y' could he cloned easily. When the researcher attempted to clone gene 'X' in the plasmid clone containing gene 'Y', gene 'X' could be cloned. The following statements were proposed to explain the above results.

A. Protein encoded by gene 'Y' is not lethal to the cell.

B. Gene 'X' has introns, which prevents its expression in *E. coli*

C. Expression of 'X' protein is lethal to the cell.

D. The 'Y' gene product inhibits the activity of 'X' protein

Which one of the following options represents a combination of correct statements to explain the observations?

1. only A and B
2. B, C and D
3. only A and D
4. A, C and D

Answer (4)

LTA
Let's Talk Academy

THE ONLY COACHING IN INDIA FOR CSIR LIFE SCIENCES CUM RESEARCH INSTITUTE

Let's Talk Academy

We maintain **THE TRADITION OF EXCELLENCE**

Once again LTA proves its supremacy in various Life Science Exams

Students Selected in CDRI Ph. D - 2018

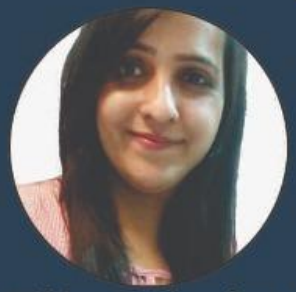
Nikita Sudarshan

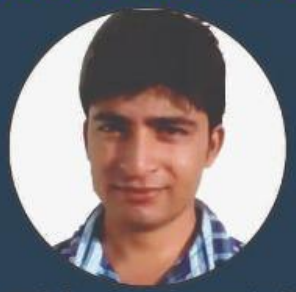
Krishna Kant Saini

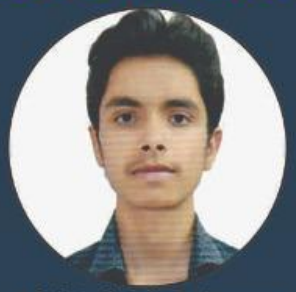
Abhishek Nirvan

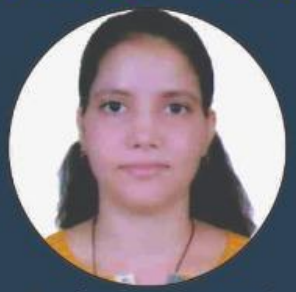
Archana Kumari

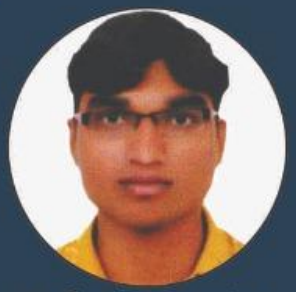
Kailash Katariya

Courses Offered : CSIR LIFE SCIENCE | DBT | GATE | M.Sc. ENTRANCE | Ph.D. ENTRANCE

Ask the EXPERT
even if you are not the student of LTA

Yes we are on Android APP also

Take 10-15 days Free Demo Class before going anywhere

Download the answer key within 24 hours from LTA website

LTA Books available on website free of cost

Online Test Series

Teaching through Scientific Attitude

Girls/Boys Hostels Available

Daily Question Practice Sheet & Weekly Test

DELHI CENTRE :
28/A, Jia Sarai Near IIT Delhi
Hauz Khas, New Delhi - 110016

JAIPUR CENTRE :
Krishna Tower , Gopalpura Flyover,
Manav Aashram, Main Tonk Road, JAIPUR

VARANASI CENTRE :
Sarweswary Hotel, 2nd Floor,
Madhav Market, Lanka, Varanasi
Mobile : +91 7309687851, 8687838306

www.letstalkacademy.com

Call : 09785333312, 09785333314