Date:

Question no 5:.

PID	AT	BT	CT	COT	TAT
P_1	6	2	9	3	3
P_2	2	5	11	9	9
P_3	8	1	23	15	15
P_4	3	0	3	0	0
P_5	4	4	15	11	11

Gantt chart:.

P_4	P_1	P_2	P_5	P_3

0 3 9 11 15 23

Date:

FCFS

Question no 1:.

PID	AT	BT	CT	COT	TAT
P_1	0	2	2	0	2
P_2	1	2	4	2	3
P_3	5	3	8	5	3
P_4	6	4	12	8	6

Grantt chart:.

P_1	P_2	IDIE	P_3	P_4

0 2 4 5 8 12

Question no 2:.

PID	AT	BT	CT	COT	TAT
P_1	2	2	4	2	2
P_2	0	1	1	0	1
P_3	2	3	7	4	5
P_4	3	5	12	7	9
P_5	4	4	16	12	12

NLT Notes

Date:

Gantt chart:-

P_2	IDLE	P_1	P_3	P_4	P_5

0 1 2 4 7 12 16

Question no 3:.

PID	AT	BT	CT	COT	TAT
P_1	0	4	4	0	4
P_2	1	2	6	4	5
P_3	2	2	8	6	6
P_4	4	3	11	8	7

Gantt chart:-

P_1	P_2	P_3	P_4

0 4 6 8 11

Question no 4:.

PID	AT	BT	CT	COT	TAT
P_1	2	6	17	11	15
P_2	5	3	24	21	14
P_3	1	8	11	3	10
P_4	0	3	3	0	3
P_5	4	4	21	17	17

Date:

Gantt chart:-

P_4	P_3	P_1	P_5	P_2

0 3 11 17 21 24

Question no5:.

PID	AT	BT	CT	COT	TAT
P_1	5	4	7	11	6
P_2	3	1	6	7	4
P_3	2	2	4	6	4
P_4	1	3	1	4	3
P_5	0	1	0	1	2

Gantt chart:-

P_5	P_4	P_3	P_2	P_1

0 1 4 6 7 11

Question no6:.

PID	AT	BT	CT	COT	TAT
P_1	4	10	10	20	16
P_2	2	7	3	10	8
P_3	6	6	20	26	20
P_4	1	2	1	3	2

Gantt chart:-

IDIE	P_4	P_2	P_1	P_3

6 1 3 10 20 26

Date

Question no 7:.

PID	AT	BT	CT	COT	TAT
P_2	0	3	10	11	11
P_4	2	5	6	3	1
P_3	1	2	8	10	9
P_1	3	1	3	8	5

Gantt chart:.

P_2	P_4	P_3	P_1

0 3 8 10 11

Question no 8:.

PID	AT	BT	CT	COT	TAT
P_1	0	9	9	0	9
P_2	1	12	21	9	20
P_3	2	1	22	21	20
P_4	3	5	27	22	24

Gantt chart:.

P_1	P_2	P_3	P_4

0 9 21 22 27

NLT Notes

Date:

Question no 9:.

PID	AT	BT	CT	COT	TAT
P_4	0	2	6	3	6
P_3	3	12	3	2	0
P_2	1	1	18	6	17
P_1	2	3	2	0	0

Gantt chart:.

P_4	P_2	P_1	P_3

0 2 3 6 18

Question no 10:.

PID	AT	BT	CT	COT	TAT
P_1	1	2	3	1	2
P_2	5	1	8	3	3
P_3	0	1	1	0	1

Gantt chart:.

P_3	P_1	P_2

0 1 3 8

Date:

SRTF

Question no 11:.

PID	AT	BT	CT	COT	TAT
P_1	0	21	2	0	2
P_2	1	2	4	2	3
P_3	5	3	8	5	3
P_4	6	4	12	8	6

Gantt chart:.

P_1	P_1	P_2	P_2	IDLE	P_3	P_3	P_3	P_4

0 1 2 3 4 5 6 7 8 12

Question no 2:-

PID	AT	BT	CT	COT	TAT
P_1	2	3	9	2	3
P_2	5	3	3	4	2
P_3	1	8	21	6	20
P_4	0	0	1	8	1
P_5	4	4	13	10	9

Gantt chart:.

P_4	P_4	P_4	P_1	P_1	P_1	P_1	P_5	P_3

0 1 2 3 4 5 6 9 13 21

Date:

Question no 3:.

PID	AT	BT	CT	COT	TAT
P_1	0	2	4	0	4
P_2	2	3	9	6	7
P_3	3	2	6	4	3

Gantt chart:.

P_1	P_1	P_1	P_1	P_3	P_3	P_2

0 1 2 3 4 5 6 9

Question no 4:.

PID	AT	BT	CT	COT	TAT
P_1	1	3	8	1	7
P_2	2	1	5	2	3
P_3	3	1	4	3	1

Gantt chart:.

IDLE	P_1	P_2	P_3	P_2	P_1

0 1 2 3 4 5 8

Date:

Question no 5:.

PID	AT	BT	CT	COT	TAT
P_1	2	1	3	2	1
P_2	3	5	8	3	5
P_3	8	12	20	8	12

Gantt chart:.

IDIE	IDIE	P_1	P_2	P_2	P_2	P_2	P_2	P_3

0 1 2 3 4 5 6 7 8 20

Question no 6:.

PID	AT	BT	CT	COT	TAT
P_1	0	1	1	0	1
P_2	3	2	5	3	2
P_3	4	3	8	5	4

Gantt chart:.

P_1	IDIE	IDIE	P_2	P_2	P_3

0 1 2 3 4 5 8

Date:

Question no 7:.

PID	AT	BT	CT	COT	TAT
P_1	0	2	4	0	4
P_2	1	1	2	1	1
P_3	2	2	6	4	4

Gantt chart:.

P_1	P_2	P_1	P_3

0 1 2 4 6

Question no 8:.

PID	AT	BT	CT	COT	TAT
P_4	0	2	8	0	8
P_1	2	4	4	8	2
P_3	1	1	2	1	1
P_2	3	6	14	2	11

Gantt chart:.

P_4	P_3	P_4	P_4	P_1	P_2

0 1 2 3 4 6 14

Date

Question no 9:-

PID	AT	BT	CT	COT	TAT
P_1	2	2	4	2	0
P_2	0	1	1	0	1
P_3	2	3	7	4	5
P_4	3	5	16	11	13
P_5	4	4	11	7	7

Gantt chart:-

P_2	IDLE	P_1	P_1	P_3	P_5	P_4

0 1 2 3 4 7 11 16

Question no 10:-

PID	AT	BT	CT	COT	TAT
P_1	0	~~4 3 2 1~~ 0	8	0	8
P_2	1	~~2~~ 1 0	3	1	2
P_3	2	~~2~~ 1 0	5	3	3
P_4	4	~~3~~ ~~2~~ 1 0	11	8	4

Gantt chart

P_1	P_2	P_2	P_3	P_3	P_1	P_1	P_1	P_4	P_4	P_4

0 1 2 3 4 5 6 7 8 9 20 21

Date:

SJF

Question no 1:.

PID	AT	BT	CT	COT	TAT
P_1	0	1	1	0	1
P_2	1	7	8	1	7
P_3	3	3	11	8	8
P_4	4	4	15	11	11

Gantt chart:.

P_1	P_2	P_3	P_4

0 1 8 11 15

Question no 2:.

PID	AT	BT	CT	COT	TAT
P_1	0	4	4	0	4
P_2	1	2	6	4	5
P_3	2	2	8	6	6
P_4	4	3	11	8	7

Gantt chart:.

P_1	P_2	P_3	P_4

0 4 6 8 11

Date:

Question no 3:.

PID	AT	BT	CT	COT	TAT
P_1	1	3	6	5	3
P_2	2	4	10	8	6
P_3	1	2	3	2	10
P_4	4	4	14	6	16

Gantt chart:.

IDIE	P_3	P_1	P_2	P_4

0 1 3 6 10 14

Question no 4:.

PID	AT
P_1	6
P_2	8
P_3	7
P_4	3

Gantt chart:.

P_2	P_1	P_3	P_4

1 2 9 16 24