← Back

Get a read on your analytical skills

Practice Quiz • 20 min • 10 total points

Congratulations! You passed!

Grade received 100% To pass 80% or higher

Go to next item

1. This practice quiz will help you get a read on the analytical skills you already have.

1 / 1 point

After you respond to each question, be sure to check the feedback you receive. This will help you check your own thinking against the expected thinking for these questions. The analytical skills assessed in this quiz will come in handy and be further developed as you progress in the program.

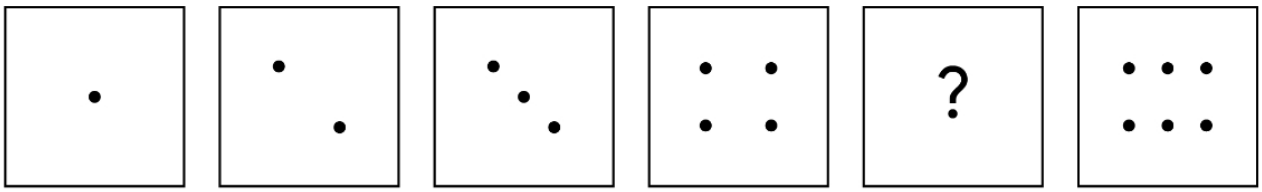

Identify the pattern from left to right in the set of blocks below and try to predict which block should replace the block with the question mark.

- ○ 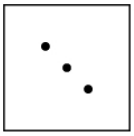
- ○ 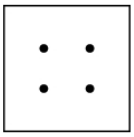
- ○ 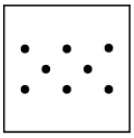
- ◉ 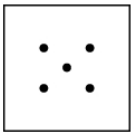

Correct

This is the missing block. The pattern of the dots increases by one in each block. Therefore, the best answer has five dots.

2.

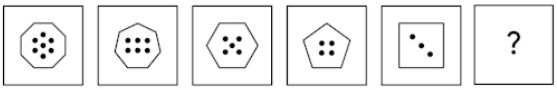

Here's a more complex pattern. Identify the pattern from left to right in the images below and try to predict which image should come next.

1 / 1 point

Based on the images above, which option comes next in the pattern?

- ○ 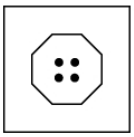
- ○ 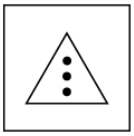
- ◉ 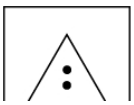

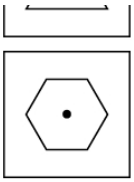

Correct
This is the next image in the sequence based on two patterns present in the series: the number of sides and the number of dots. Moving from left to right, both decrease by one. Given these patterns, if the previous block contained a shape with four sides and three dots, then the next shape should have three sides and two dots.

3. Now, find a pattern in a different format. Select the next number in the sequence:

1 / 1 point

Fill in the blank: 9, 13, 17, 21, 25, 29, _____

- 55
- 33
- 25
- 10

Correct
The correct answer is 33. The pattern of numbers are all increasing, and the difference between each number is 4.

4. The following numbers are in a sequence from left to right. Determine the pattern and decide which number should come next:

1 / 1 point

Fill in the blank: 4, 9, 16, 25, 36, 49, _____

- 64
- 62
- 81
- 30

Correct
The next number in the series is 64. There are two patterns in the sequence. One is that each number is squared and then the number being squared is increased by one (e.g., 2^2, 3^2, 4^2, 5^2, 6^2, 7^2). The second pattern is in the difference between the numbers in the sequence: 9 - 4 = 5, 16 - 9 = 7, 25 - 16 = 9, and so on.

5.

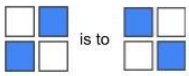

The following question is about recognizing and matching patterns in shapes that are the same, but viewed from different angles.

1 / 1 point

Two shapes are similar when one can become the other after a rotation clockwise ↻ or counterclockwise ↺, or a reflection horizontally ↔ and/or vertically ↕.

Your task is to choose the figure that completes the statement. Pay attention to the pattern by which the first and second shapes are related, and then figure out which choice matches shape 3. Fill in the blank:

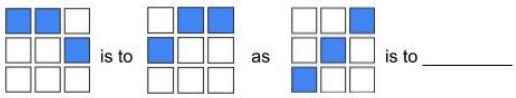

Select the image below that completes the statement.

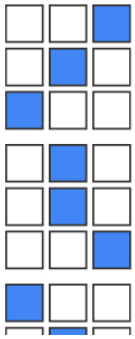

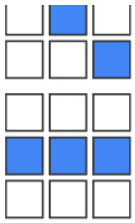

Correct
This image completes the statement. The first image in the statement is reflected in the second image. To complete the analogy, the answer would be an image that is a side-by-side reflection of the third image.

6.

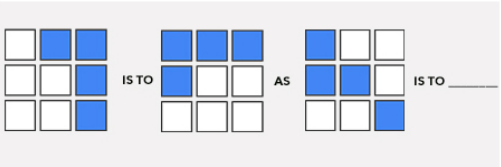

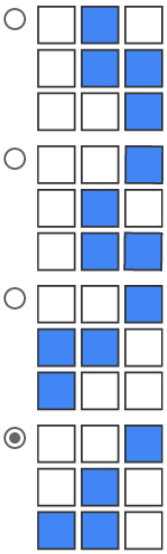

The following question is about recognizing and matching patterns in shapes that are the same, but viewed from different angles. Two shapes are similar when one can become the other after a rotation clockwise ↻ or counterclockwise ↺, or a reflection horizontally ↔ and/or vertically ↕.

1 / 1 point

Your task is to choose the figure that completes the statement. Fill in the blank:

Which image completes it?

Correct
Since the pattern in the first image was rotated 90 degrees counter-clockwise, this image completes the statement.

7. The following series of codes are in a sequence from left to right. There is a repeating pattern that you will notice. Determine the pattern and decide which code should come next.

1 / 1 point

Fill in the blank: A1, B3, C5, D7, E9, F11, G13, _____

- (●) H15
- ( ) H16
- ( ) J15
- ( ) D17

Correct
The patterns of this series are the letters listed alphabetically and the numbers increasing by two with each new set. Therefore, following that pattern, the next code would be H15.

8. The following series of codes are in a sequence from left to right. There is a repeating pattern that you will notice. Determine the pattern and decide which sequence of letters should come next.

1 / 1 point

Fill in the blank: A, AA, AAA, B, BA, BAA, BAAA, BB, BBA, BBAA, BBAAA, BBB, _____

- ○ BBBB
- ○ BBAA
- ○ BBAAA
- ◉ BBBA

Correct
The pattern in this sequence follows the letter A. A is added until there are three As, which is when the letter B takes the place of the previous As, and the pattern continues. Therefore, BBBA is next in the series.

9. Now, identify patterns in a word problem using a data visualization. There are 12 chocolates in a box: eight have caramel filling, six have coconut filling, and two have both caramel and coconut filling. Choose the best image that describes this box of chocolates.

1 / 1 point

○
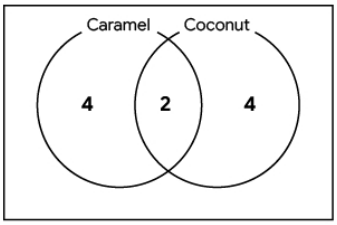

◉
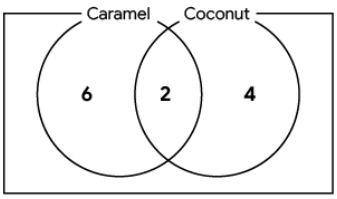

○
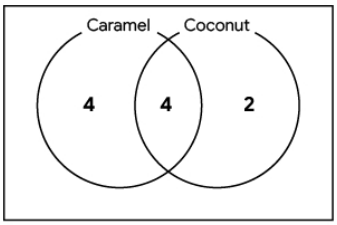

○
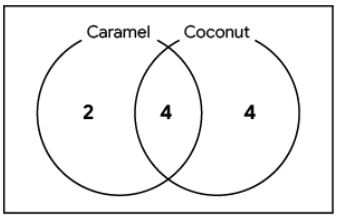

Correct
This diagram depicts six chocolates with caramel filling only, four chocolates with coconut filling only, two chocolates with both caramel and coconut filling, and the total number of chocolates is 12.

10. There are 10 children in a class and they have all brought sandwiches for lunch: five children have sandwiches with peanut butter, six children have sandwiches with jelly, and three children have sandwiches with both peanut butter and jelly.

1 / 1 point

Find out how many children have sandwiches with neither peanut butter nor jelly and choose the image that describes the situation best.

○

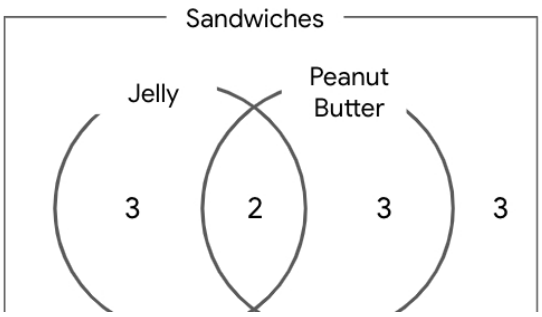

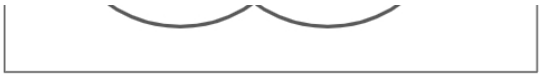

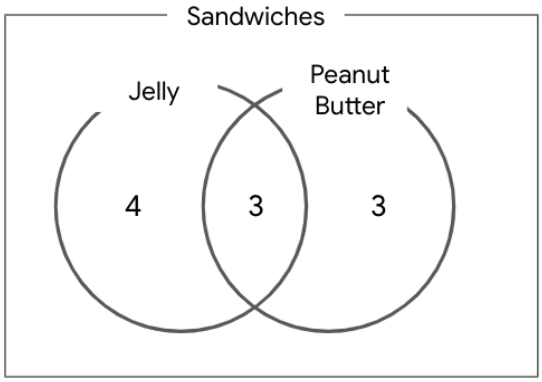

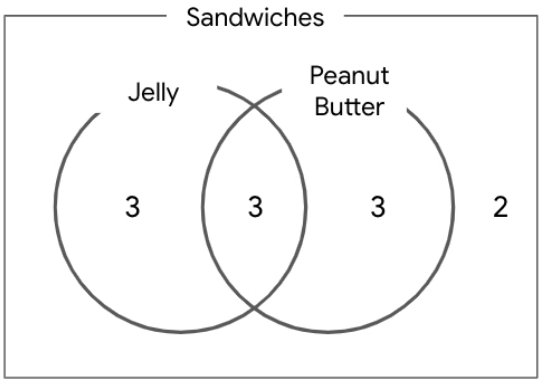

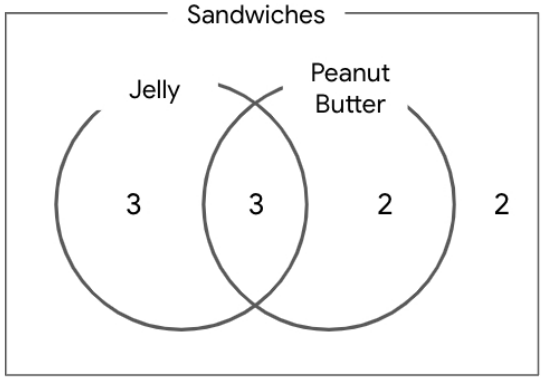

Correct

In this diagram, there are six sandwiches with jelly, five sandwiches with peanut butter, and three sandwiches with both. This means that there are (5 + 6 - 3 = 8) eight sandwiches with either peanut butter or jelly. There are a total of 10 children. Consider: 10 - 8 = 2. This means two children have neither peanut butter nor jelly in their sandwiches.