NTA CUET UG May and June 2025

Application No	253510501563
Candidate Name	RAKESH LENKA
Roll No.	OR09001391
Test Date	22/05/2025
Test Time	3:00 PM - 6:00 PM
Subject	22MayShift2 Subject Combination 2

Section : **General Test**

Q.1

Match **List-I** with **List-II**

List-I	**List-II**
(Book)	**(Author)**
(A) A Bend in the River	(I) Mulk Raj Anand
(B) A Mercy	(II) V.S. Naipaul
(C) A Thousand Splendid Sons	(III) Tony Morrison
(D) Coolie	(IV) Khaled Hosseini

Choose the **correct** answer from the options given below:

1. (A) - (II), (B) - (III), (C) - (I), (D) - (IV)
2. (A) - (I), (B) - (III), (C) - (II), (D) - (IV)
3. (A) - (I), (B) - (II), (C) - (IV), (D) - (III)
4. (A) - (II), (B) - (III), (C) - (IV), (D) - (I)

Options
1. 1
2. 2
3. 3
4. 4

Question Type : **MCQ**
Question ID : **226895700023**
Option 1 ID : **2268952714166**
Option 2 ID : **2268952714167**
Option 3 ID : **2268952714168**
Option 4 ID : **2268952714169**
Status : **Answered**
Chosen Option : **4**

Q.2

If all the numbers from 5 to 85 which are exactly divisible by 5 are arranged in descending order, then which of the below given numbers shall come at the eleventh place from the bottom ?

1. 35
2. 65
3. 55
4. 45

Options
1. 1
2. 2
3. 3
4. 4

Question Type : **MCQ**
Question ID : **226895699984**
Option 1 ID : **2268952714010**
Option 2 ID : **2268952714011**
Option 3 ID : **2268952714012**
Option 4 ID : **2268952714013**
Status : **Answered**
Chosen Option : **3**

Q.3

Select the term that will come next in the following series.

BE, DG, FK, HQ, ?

1. JY
2. JX
3. YJ
4. JU

Options
1. 1
2. 2
3. 3
4. 4

Question Type : **MCQ**
Question ID : **226895699991**
Option 1 ID : **2268952714038**
Option 2 ID : **2268952714039**
Option 3 ID : **2268952714040**
Option 4 ID : **2268952714041**
Status : **Not Answered**
Chosen Option : **--**

Q.4

Match **List-I** with **List-II**

List-I	**List-II**
Goal No.	**Sustainable Development Goals**
(A) Goal 3	(I) Zero Hunger
(B) Goal 2	(II) Clean water and sanitation
(C) Goal 6	(III) Affordable and Clean Energy
(D) Goal 7	(IV) Good health and well-being

Choose the **correct** answer from the options given below:

1. (A) - (IV), (B) - (II), (C) - (III), (D) - (I)
2. (A) - (IV), (B) - (I), (C) - (III), (D) - (II)
3. (A) - (IV), (B) - (I), (C) - (II), (D) - (III)
4. (A) - (III), (B) - (IV), (C) - (I), (D) - (II)

Options
1. 1
2. 2
3. 3
4. 4

Question Type : **MCQ**
Question ID : **226895700025**
Option 1 ID : **2268952714174**
Option 2 ID : **2268952714175**
Option 3 ID : **2268952714176**
Option 4 ID : **2268952714177**
Status : **Answered**
Chosen Option : **1**

Q.5

Which of the following are non-conventional sources of energy?

(A) Wind Power

(B) Tidal Energy

(C) Natural Gas

(D) Geo Thermal Energy

Choose the ***correct*** answer from the options given below:

1. (A), (B) and (D) only
2. (A), (B) and (C) only
3. (B), (C) and (D) only
4. (A), (C) and (D) only

Options
1. 1
2. 2
3. 3
4. 4

Question Type : **MCQ**
Question ID : **226895700016**
Option 1 ID : **2268952714138**
Option 2 ID : **2268952714139**
Option 3 ID : **2268952714140**
Option 4 ID : **2268952714141**
Status : **Answered**
Chosen Option : **1**

Q.6

Night Watch, by Jayne Anne Phillips (Knopf) received which of the following prestigious Award in 2024 ?

1. International Booker Prize
2. Screenwriters Guild of America Award
3. Nobel Prize for literature
4. Pulitzer Prize

Options
1. 1
2. 2
3. 3
4. 4

Question Type : **MCQ**
Question ID : **226895700015**
Option 1 ID : **2268952714134**
Option 2 ID : **2268952714135**
Option 3 ID : **2268952714136**
Option 4 ID : **2268952714137**
Status : **Not Answered**
Chosen Option : **--**

Q.7

2, 4, 5, 2, 4, 8, 2, 4, 7, 8, 12, 4,

The **mode** of given data is :

1. 8
2. 4
3. 6
4. 7

Options
1. 1
2. 2
3. 3
4. 4

Question Type : **MCQ**
Question ID : **226895699979**
Option 1 ID : **2268952713990**
Option 2 ID : **2268952713991**
Option 3 ID : **2268952713992**
Option 4 ID : **2268952713993**
Status : **Answered**
Chosen Option : **2**

Q.8

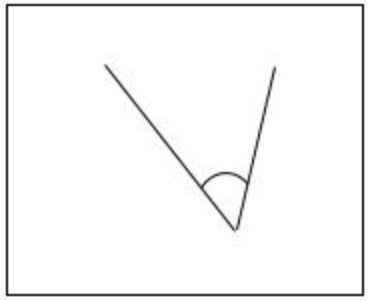

Select the option in which the given figure is embedded.

1. 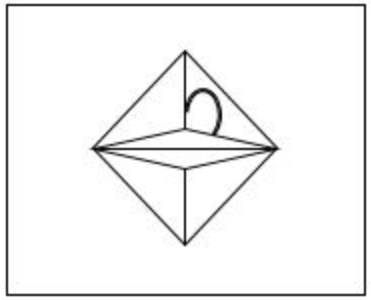

2. 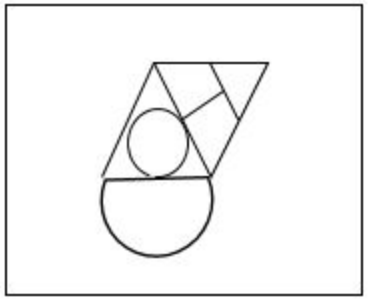

3. 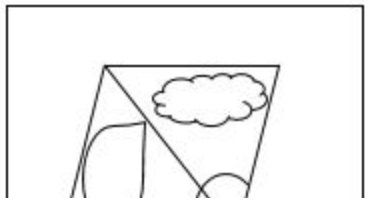

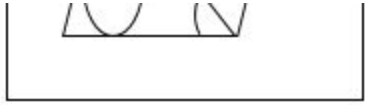

4. 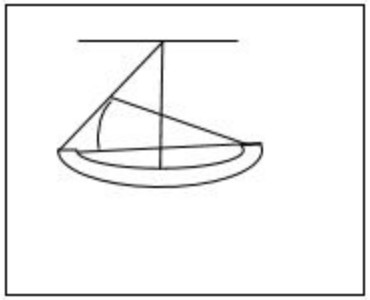

Options 1. 1
2. 2
3. 3
4. 4

Question Type : **MCQ**
Question ID : **226895699998**
Option 1 ID : **2268952714066**
Option 2 ID : **2268952714067**

Option 3 ID : **2268952714068**
Option 4 ID : **2268952714069**
Status : **Answered**
Chosen Option : **3**

Q.9

Three of the following four materials are alike in a certain way and one is different. Find the odd one out.

1. Brass
2. Iron
3. Copper
4. Silver

Options
1. 1
2. 2
3. 3
4. 4

Question Type : **MCQ**
Question ID : **226895700001**
Option 1 ID : **2268952714078**
Option 2 ID : **2268952714079**
Option 3 ID : **2268952714080**
Option 4 ID : **2268952714081**
Status : **Answered**
Chosen Option : **1**

Q.10

Kanika drives 6 km west from her home and turns left and drives 3 km and then turns left again and drives 10 km to reach her office. What is the shortest distance between her home and office ?

1. 10
2. 5
3. 4
4. 9

Options
1. 1
2. 2
3. 3
4. 4

Question Type : **MCQ**
Question ID : **226895699997**
Option 1 ID : **2268952714062**
Option 2 ID : **2268952714063**
Option 3 ID : **2268952714064**
Option 4 ID : **2268952714065**
Status : **Answered**
Chosen Option : **2**

Q.11

When white light is dispersed into its seven-colour components by a prism, which color of light bends the least?

1. Yellow
2. Violet
3. Green
4. Red

Options
1. 1
2. 2
3. 3
4. 4

Question Type : **MCQ**
Question ID : **226895700010**
Option 1 ID : **2268952714114**
Option 2 ID : **2268952714115**
Option 3 ID : **2268952714116**
Option 4 ID : **2268952714117**
Status : **Answered**
Chosen Option : **4**

Q.12

There exist three numbers in the ratio of **3 : 2 : 7** such that the sum of their squares is equal to 558. The three numbers will be respectively:

1. 9, 4, 14
2. 9, 6, 21
3. 6, 4, 14
4. 12, 8, 28

Options
1. 1
2. 2
3. 3
4. 4

Question Type : **MCQ**
Question ID : **226895699982**
Option 1 ID : **2268952714002**
Option 2 ID : **2268952714003**
Option 3 ID : **2268952714004**
Option 4 ID : **2268952714005**
Status : **Answered**
Chosen Option : **2**

Q.13

What will be the angle between hour hand and minute hand of the clock at 7:15 ?

1. 154°
2. 155°
3. 127.5^o
4. 255°

Options
1. 1
2. 2
3. 3
4. 4

Question Type : **MCQ**
Question ID : **226895699994**
Option 1 ID : **2268952714050**
Option 2 ID : **2268952714051**
Option 3 ID : **2268952714052**
Option 4 ID : **2268952714053**
Status : **Answered**
Chosen Option : **3**

Q.14

How many meters of cloth 6 metre wide will be required to make a conical tent, the radius of whose base is 21m and height is 20m ?

1. 209 metre
2. 627 metre
3. 638 metre
4. 319 metre

Options
1. 1
2. 2
3. 3
4. 4

Question Type : **MCQ**
Question ID : **226895699986**
Option 1 ID : **2268952714018**
Option 2 ID : **2268952714019**
Option 3 ID : **2268952714020**
Option 4 ID : **2268952714021**
Status : **Answered**
Chosen Option : **4**

Q.15

If it was a Monday on 1 January 2018, what was the day of the week on 29 December 2018.

1. Saturday
2. Sunday
3. Monday
4. Tuesday

Options
1. 1
2. 2
3. 3
4. 4

Question Type : **MCQ**
Question ID : **226895699993**
Option 1 ID : **2268952714046**
Option 2 ID : **2268952714047**
Option 3 ID : **2268952714048**
Option 4 ID : **2268952714049**
Status : **Answered**
Chosen Option : **1**

Q.16

A motor boat can travel at 15km/hr in still water. It traveled 63 km downstream in a river and then returned taking altogether 10 hr. What is the rate of flow of the river?

1. 3 km/hr
2. 6 km/hr
3. 3.5 km/hr
4. 5 km/hr

Options
1. 1
2. 2
3. 3
4. 4

Question Type : **MCQ**
Question ID : **226895699987**
Option 1 ID : **2268952714022**
Option 2 ID : **2268952714023**
Option 3 ID : **2268952714024**
Option 4 ID : **2268952714025**
Status : **Answered**
Chosen Option : **2**

Q.17

Select the combination of letters that when sequentially placed from left to right in the gaps of the given letter series will complete the series.

cc_ _ceeccde_ _ _ccde_ee

1. ecdecc
2. eecdec
3. deceec
4. dceecd

Options
1. 1
2. 2
3. 3
4. 4

Question Type : **MCQ**
Question ID : **226895700002**
Option 1 ID : **2268952714082**
Option 2 ID : **2268952714083**
Option 3 ID : **2268952714084**
Option 4 ID : **2268952714085**
Status : **Answered**
Chosen Option : **3**

Q.18

Arrange the following religious teachers in chronological order, beginning with the earliest to the last.

(A) Shaikh Ahmad Sirhindi

(B) Basavanna

(C) Vallabhacharya

(D) Andal

Choose the **correct** answer from the options given below:

1. (A), (D), (B), (C)
2. (D), (C), (B), (A)
3. (D), (B), (C), (A)
4. (C), (B), (D), (A)

Options
1. 1
2. 2
3. 3
4. 4

Question Type : **MCQ**
Question ID : **226895700007**
Option 1 ID : **2268952714102**
Option 2 ID : **2268952714103**
Option 3 ID : **2268952714104**
Option 4 ID : **2268952714105**
Status : **Not Answered**
Chosen Option : **--**

Q.19

The Brahmaputra river enters India through which of the following State ?

1. Assam
2. Arunachal Pradesh
3. Sikkim
4. Meghalaya

Options
1. 1
2. 2
3. 3
4. 4

Question Type : **MCQ**
Question ID : **226895700018**
Option 1 ID : **2268952714146**
Option 2 ID : **2268952714147**
Option 3 ID : **2268952714148**
Option 4 ID : **2268952714149**
Status : **Answered**
Chosen Option : **2**

Q.20

There is a family of five members : K, L, M, N and O. Among them, there is one married couple. O is unmarried and is the brother of K, N is the sister of O, M is the only married female and the mother of N. L and O are the only males in the group. Who is the father of K ?

1. O
2. K
3. M
4. L

Options
1. 1
2. 2
3. 3
4. 4

Question Type : **MCQ**
Question ID : **226895699992**
Option 1 ID : **2268952714042**
Option 2 ID : **2268952714043**
Option 3 ID : **2268952714044**
Option 4 ID : **2268952714045**
Status : **Answered**
Chosen Option : **4**

Q.21

P can build a wall in the same time in which Q and R together can do it. If P and Q together could do it in 30 days and R alone in 40 days, in what time could Q alone do it ?

1. 240 days
2. 120 days
3. 35 days
4. 60 days

Options
1. 1
2. 2
3. 3
4. 4

Question Type : **MCQ**
Question ID : **226895699985**
Option 1 ID : **2268952714014**
Option 2 ID : **2268952714015**
Option 3 ID : **2268952714016**
Option 4 ID : **2268952714017**
Status : **Answered**
Chosen Option : **4**

Q.22

In the following question, which one set of letters when sequentially placed at the gaps in the given series shall complete it :

FA_O_F_V_R _A_OR

1. VFOARV
2. VRAOFV
3. VRAVFO
4. ARVOFV

Options
1. 1
2. 2
3. 3
4. 4

Question Type : **MCQ**
Question ID : **226895699996**
Option 1 ID : **2268952714058**
Option 2 ID : **2268952714059**
Option 3 ID : **2268952714060**
Option 4 ID : **2268952714061**
Status : **Not Answered**
Chosen Option : **--**

Q.23

Which of the following State of India does not share border with Nepal ?

1. Uttar Pradesh
2. Bihar
3. Assam
4. Sikkim

Options
1. 1
2. 2
3. 3
4. 4

Question Type : **MCQ**
Question ID : **226895700019**
Option 1 ID : **2268952714150**
Option 2 ID : **2268952714151**
Option 3 ID : **2268952714152**
Option 4 ID : **2268952714153**
Status : **Answered**
Chosen Option : **3**

Q.24

In which year was Sanchi declared as a World Heritage Site?

1. 1948
2. 1914
3. 1989
4. 1923

Options
1. 1
2. 2
3. 3
4. 4

Question Type : **MCQ**
Question ID : **226895700008**
Option 1 ID : **2268952714106**
Option 2 ID : **2268952714107**
Option 3 ID : **2268952714108**
Option 4 ID : **2268952714109**
Status : **Not Answered**
Chosen Option : **--**

Q.25

In a simultaneous throw of a pair of dice, what is the probability of getting a total more than 8 ?

1. $\frac{5}{12}$
2. $\frac{5}{18}$
3. $\frac{1}{4}$
4. $\frac{7}{18}$

Options
1. 1
2. 2
3. 3
4. 4

Question Type : **MCQ**
Question ID : **226895699983**
Option 1 ID : **2268952714006**
Option 2 ID : **2268952714007**
Option 3 ID : **2268952714008**
Option 4 ID : **2268952714009**
Status : **Marked For Review**
Chosen Option : **3**

Q.26

The DPT Triple Vaccine given to young children does not help protect them against which of the following disease ?

1. Polio
2. Pertussis
3. Diptheria
4. Tetanus

Options
1. 1
2. 2
3. 3
4. 4

Question Type : **MCQ**
Question ID : **226895700012**
Option 1 ID : **2268952714122**
Option 2 ID : **2268952714123**
Option 3 ID : **2268952714124**
Option 4 ID : **2268952714125**
Status : **Answered**
Chosen Option : **3**

Q.27

Which Article of the Constitution of India provides for an independent Election Commission for the superintendence, direction and control of the electoral roll and the conduct of elections in India ?

1. Article 312
2. Article 315
3. Article 324
4. Article 330

Options
1. 1
2. 2
3. 3
4. 4

Question Type : **MCQ**
Question ID : **226895700020**
Option 1 ID : **2268952714154**
Option 2 ID : **2268952714155**
Option 3 ID : **2268952714156**
Option 4 ID : **2268952714157**
Status : **Answered**
Chosen Option : **3**

Q.28

Pulkit is ranked 18th from the top in his class. When counted from the bottom, he is ranked 37th. What is the total number of students in the class ?

1. 55
2. 56
3. 53
4. 54

Options
1. 1
2. 2
3. 3
4. 4

Question Type : **MCQ**
Question ID : **226895700003**
Option 1 ID : **2268952714086**
Option 2 ID : **2268952714087**
Option 3 ID : **2268952714088**
Option 4 ID : **2268952714089**
Status : **Answered**
Chosen Option : **3**

Q.29

Which among the following is the highest layer of atmosphere when measured from the sea level ?

1. Stratosphere
2. Mesosphere
3. Exosphere
4. Troposphere

Options
1. 1
2. 2
3. 3
4. 4

Question Type : **MCQ**
Question ID : **226895700011**
Option 1 ID : **2268952714118**
Option 2 ID : **2268952714119**
Option 3 ID : **2268952714120**
Option 4 ID : **2268952714121**
Status : **Answered**
Chosen Option : **3**

Q.30

Among the following satellites, which one was renamed as Kalpana-1 on 5th February 2003, after the death of the India-born American Astronaut Kalpana Chawla?

1. METSAT
2. YOUTHSAT
3. HEMSAT
4. SARAL

Options
1. 1
2. 2
3. 3
4. 4

Question Type : **MCQ**
Question ID : **226895700024**
Option 1 ID : **2268952714170**
Option 2 ID : **2268952714171**
Option 3 ID : **2268952714172**
Option 4 ID : **2268952714173**
Status : **Answered**
Chosen Option : **2**

Q.31

The origins of the famous Pochampalli Saree can be attributed to which of the following States ?

1. Telangana
2. Kerala
3. Tamil Nadu
4. Odisha

Options
1. 1
2. 2
3. 3
4. 4

Question Type : **MCQ**
Question ID : **226895700006**
Option 1 ID : **2268952714098**
Option 2 ID : **2268952714099**
Option 3 ID : **2268952714100**
Option 4 ID : **2268952714101**
Status : **Answered**
Chosen Option : **1**

Q.32

Which among the following are Minor Relief features on the Ocean floor ?

(A) Guyots

(B) Submarine Canyons

(C) Seamount

(D) Continental slope

Choose the ***correct*** answer from the options given below:

1. (A), (B) and (D) only
2. (A), (B) and (C) only
3. (B), (C) and (D) only
4. (A), (C) and (D) only

Options
1. 1
2. 2
3. 3
4. 4

Question Type : **MCQ**
Question ID : **226895700017**
Option 1 ID : **2268952714142**
Option 2 ID : **2268952714143**
Option 3 ID : **2268952714144**
Option 4 ID : **2268952714145**
Status : **Not Answered**
Chosen Option : **--**

Q.33

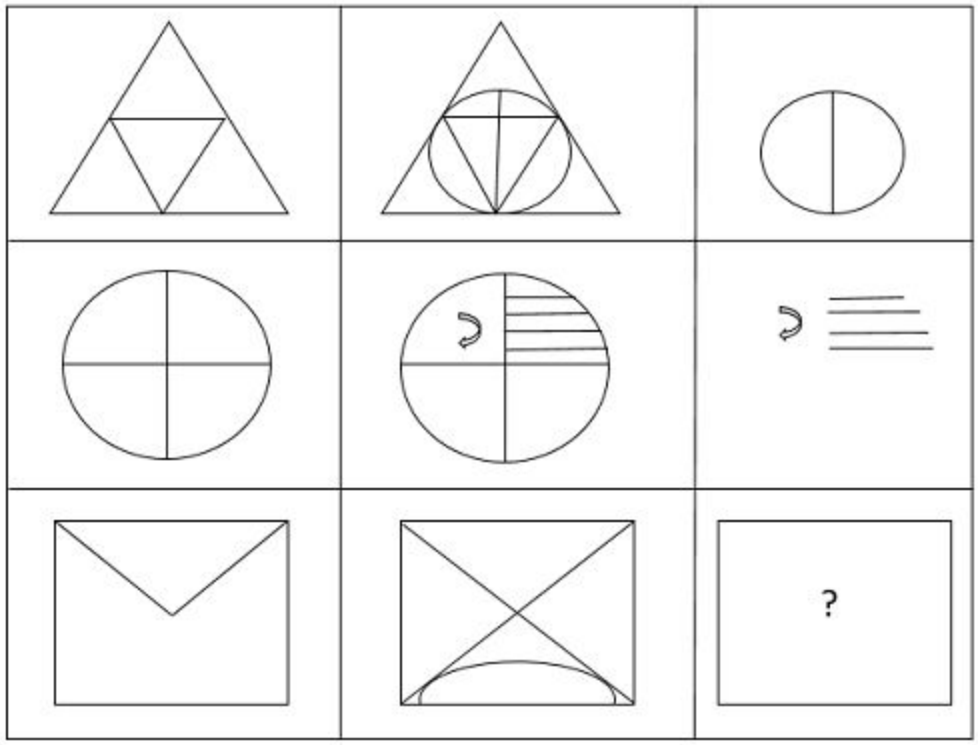

Select the answer figure which completes the figure matrix ?

1. 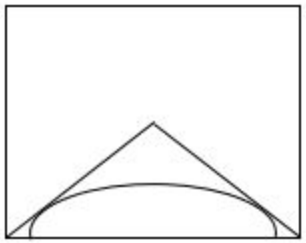

2. 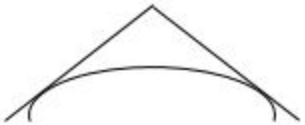

3. 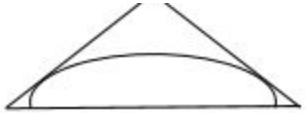

4. 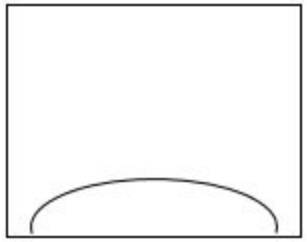

Options
1. 1
2. 2
3. 3
4. 4

Question Type : **MCQ**
Question ID : **226895699999**

Option 1 ID : **2268952714070**
Option 2 ID : **2268952714071**
Option 3 ID : **2268952714072**
Option 4 ID : **2268952714073**
Status : **Answered**
Chosen Option : **2**

Q.34

If $2x + 3y - 8 = 0$ and $3x - 2y - 12 = 0$, then $4x^2+y^2-4x$ is equal to:

1. 64
2. 16
3. -48
4. 48

Options
1. 1
2. 2
3. 3
4. 4

Question Type : **MCQ**
Question ID : **226895699990**
Option 1 ID : **2268952714034**
Option 2 ID : **2268952714035**
Option 3 ID : **2268952714036**
Option 4 ID : **2268952714037**
Status : **Answered**
Chosen Option : **4**

Q.35

If A = 1 and ANT = 35 then KAS = ?

1. 31
2. 39
3. 97
4. 93

Options
1. 1
2. 2
3. 3
4. 4

Question Type : **MCQ**
Question ID : **226895699995**
Option 1 ID : **2268952714054**
Option 2 ID : **2268952714055**
Option 3 ID : **2268952714056**
Option 4 ID : **2268952714057**
Status : **Answered**
Chosen Option : **1**

Q.36

In which of the following year did Nagaland, one of the 'Seven Sisters' of the North-East, come into existence as the 16th state of the Indian Republic ?

1. 1957
2. 1960
3. 1963
4. 1965

Options
1. 1
2. 2
3. 3
4. 4

Question Type : **MCQ**
Question ID : **226895700021**
Option 1 ID : **2268952714158**
Option 2 ID : **2268952714159**
Option 3 ID : **2268952714160**
Option 4 ID : **2268952714161**
Status : **Answered**
Chosen Option : **3**

Q.37

Out of 6 men and 4 women, a committee of 5 members is to be formed so that it has 2 women and 3 men. In how many different ways can it be done :

1. 360
2. 60
3. 720
4. 120

Options
1. 1
2. 2
3. 3
4. 4

Question Type : **MCQ**
Question ID : **226895699976**
Option 1 ID : **2268952713978**
Option 2 ID : **2268952713979**
Option 3 ID : **2268952713980**
Option 4 ID : **2268952713981**
Status : **Answered**
Chosen Option : **4**

Q.38

Seven people, A, B, C, D, E, F and G are sitting in a circle facing the center and playing cards. E is neighbour of A and D. G is not between F and C. B is not neighbor of G and D. F is the immediate right of A.

Which of the following statements are correct ?

(A) A and B are sitting adjacent to each other.

(B) A is sitting immediately right of E.

(C) F is second to the left of C.

(D) F and C are neighbors of B

Choose the correct answer from the options given below :

1. (C) and (D) only
2. (B), (C) and (D) only
3. (A), (B) and (C) only
4. (A), (B) and (D) only

Options
1. 1
2. 2
3. 3
4. 4

Question Type : **MCQ**
Question ID : **226895700000**
Option 1 ID : **2268952714074**
Option 2 ID : **2268952714075**
Option 3 ID : **2268952714076**
Option 4 ID : **2268952714077**
Status : **Answered**
Chosen Option : **2**

Q.39

The average of marks of 15 papers is 45. The average of marks of the first 8 papers is 48 and that of the last 8 papers is 40. The marks of the eight paper will be :

1. 29
2. 28
3. 39
4. 38

Options
1. 1
2. 2
3. 3
4. 4

Question Type : **MCQ**
Question ID : **226895699988**
Option 1 ID : **2268952714026**
Option 2 ID : **2268952714027**
Option 3 ID : **2268952714028**
Option 4 ID : **2268952714029**
Status : **Answered**
Chosen Option : **1**

Q.40

Match **List-I** with **List-II**

List-I	**List-II**
(A) The least number that must be subtracted from 2025 to get a number exactly divisible by 17.	(I) 5
(B) The least number that must be added to 1057^5 to get a number exactly divisible by 23.	(II) 2
(C) Unit digit of $6^{15}-7^4$	(III) 0
(D) The product of any number and the 1st whole number is :	(IV) 1

Choose the **correct** answer from the options given below:

1. (A) - (I), (B) - (II), (C) - (III), (D) - (IV)
2. (A) - (II), (B) - (IV), (C) - (I), (D) - (III)
3. (A) - (II), (B) - (I), (C) - (III), (D) - (IV)
4. (A) - (II), (B) - (IV), (C) - (III), (D) - (I)

Options
1. 1
2. 2
3. 3
4. 4

Question Type : **MCQ**
Question ID : **226895699978**
Option 1 ID : **2268952713986**
Option 2 ID : **2268952713987**
Option 3 ID : **2268952713988**
Option 4 ID : **2268952713989**
Status : **Answered**
Chosen Option : **2**

Q.41

Five boys J, K, L, M and T are standing in a queue one after the other (not necessarily in the same order). There is only one boy between K and L. There are four boys behind J. T is three places ahead of L.Three of the following four pairs are alike in a certain way.

(A) TM

(B) JK

(C) KL

(D) TL

Choose the ***PAIRS*** which are alike in certain way from the options given below:

1. (A), (B) and (C) only
2. (B), (C) and (D) only
3. (A), (C) and (D) only
4. (A), (B) and (D) only

Options
1. 1
2. 2
3. 3
4. 4

Question Type : **MCQ**
Question ID : **226895700004**
Option 1 ID : **2268952714090**
Option 2 ID : **2268952714091**
Option 3 ID : **2268952714092**
Option 4 ID : **2268952714093**
Status : **Answered**
Chosen Option : **1**

Q.42

Put the following historical events in chronological order:

(A) Dandi March

(B) Swadeshi Movement

(C) Chauri Chaura incident

(D) Home Rule Movement

Choose the **correct** answer from the options given below:

1. (A), (C), (D), (B)
2. (B), (D), (C), (A)
3. (B), (A), (D), (C)
4. (C), (D), (B), (A)

Options
1. 1
2. 2
3. 3
4. 4

Question Type : **MCQ**
Question ID : **226895700009**
Option 1 ID : **2268952714110**
Option 2 ID : **2268952714111**
Option 3 ID : **2268952714112**
Option 4 ID : **2268952714113**
Status : **Answered**
Chosen Option : **3**

Q.43

The equation of the line which makes equal intercepts on the axis and passes through the point **(2,5)** shall be :

1. 2X + 2Y = 7
2. 2X + Y = 7
3. X + 2Y =7
4. X + Y = 7

Options
1. 1
2. 2
3. 3
4. 4

Question Type : **MCQ**
Question ID : **226895699989**
Option 1 ID : **2268952714030**
Option 2 ID : **2268952714031**
Option 3 ID : **2268952714032**
Option 4 ID : **2268952714033**
Status : **Answered**
Chosen Option : **4**

Q.44

Which of the following should not be considered as an effective Trade Policy Reform ?

1. Reduction of Quantitative Restriction on Foreign Trade, Imports and Exports
2. Reduction of Tariff Rates
3. Removal of Licensing procedure for Imports
4. Reduction in the taxes on individual incomes of tax payers

Options
1. 1
2. 2
3. 3
4. 4

Question Type : **MCQ**
Question ID : **226895700022**
Option 1 ID : **2268952714162**
Option 2 ID : **2268952714163**
Option 3 ID : **2268952714164**
Option 4 ID : **2268952714165**
Status : **Answered**
Chosen Option : **3**

Q.45

Who among the following is known for his research on the fossils of the Indian subcontinent?

1. Prasanta Chandra Mahalanobis
2. Subrahmanyan Chandrasekhar
3. Raj Reddy
4. Birbal Sahni

Options
1. 1
2. 2
3. 3
4. 4

Question Type : **MCQ**
Question ID : **226895700013**
Option 1 ID : **2268952714126**
Option 2 ID : **2268952714127**
Option 3 ID : **2268952714128**
Option 4 ID : **2268952714129**
Status : **Answered**
Chosen Option : **1**

Q.46

The area of a right-angled triangle with hypotenuse 17 cm and one side being 8 cm shall be :

1. 68 cm^2
2. 60 cm^2
3. 120 cm^2
4. 136 cm^2

Options
1. 1
2. 2
3. 3
4. 4

Question Type : **MCQ**
Question ID : **226895699977**
Option 1 ID : **2268952713982**
Option 2 ID : **2268952713983**
Option 3 ID : **2268952713984**
Option 4 ID : **2268952713985**
Status : **Answered**
Chosen Option : **2**

Q.47

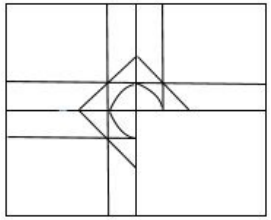

Study the given pattern carefully and select the figure that will complete the pattern given in the question figure .

1. 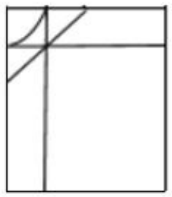

2. 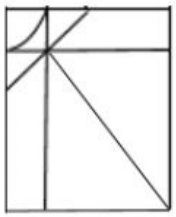

3. 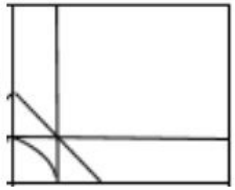

4. 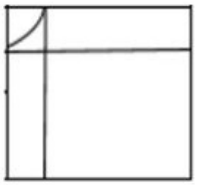

Options
1. 1
2. 2
3. 3
4. 4

Question Type : **MCQ**
Question ID : **226895700005**
Option 1 ID : **2268952714094**
Option 2 ID : **2268952714095**
Option 3 ID : **2268952714096**
Option 4 ID : **2268952714097**
Status : **Answered**
Chosen Option : **1**

Q.48

If a certain sum becomes three times in 4 years at compound interest, then in how many years, will it become 9 times ?

1. 12
2. 10
3. 8
4. 6

Options
1. 1
2. 2
3. 3
4. 4

Question Type : **MCQ**
Question ID : **226895699981**
Option 1 ID : **2268952713998**
Option 2 ID : **2268952713999**
Option 3 ID : **2268952714000**
Option 4 ID : **2268952714001**
Status : **Not Answered**
Chosen Option : **--**

Q.49

Ramakant Rath, the eminent poet and scholar in Odia literature, passed away on :

1. 10th March 2023
2. 16th March 2025
3. 16th March 2020
4. 30th April 2025

Options
1. 1
2. 2
3. 3
4. 4

Question Type : **MCQ**
Question ID : **226895700014**
Option 1 ID : **2268952714130**
Option 2 ID : **2268952714131**
Option 3 ID : **2268952714132**
Option 4 ID : **2268952714133**
Status : **Not Answered**
Chosen Option : **--**

Q.50

If selling price of an article is $\frac{7}{6}$ of its cost price. Then the profit percentage in the transaction is :

1. $8\frac{1}{3}\%$
2. $8\frac{2}{3}\%$
3. $16\frac{2}{3}\%$
4. $16\frac{1}{3}\%$

Options
1. 1
2. 2
3. 3
4. 4

Question Type : **MCQ**
Question ID : **226895699980**
Option 1 ID : **2268952713994**
Option 2 ID : **2268952713995**
Option 3 ID : **2268952713996**
Option 4 ID : **2268952713997**
Status : **Answered**
Chosen Option : **3**

Section : **English**

Comprehension:

Read the given passage and answer the four questions that follow.

I was raised by a teacher. My mother is a professor of early education. And from the time I went to kindergarten through my senior year in high school, I went to public schools. I wouldn't trade that education and experience for anything.

I had incredible teachers. As I look at my life today, the things I value most about myself- my imagination, my love of acting, my passion for writing, my love of learning, my curiosity- all come from how I was parented and taught.

And none of these qualities that I've just mentioned, none of these qualities that I prize so deeply, that have brought me so much joy, that have brought me so much professional success- none of these qualities that make me who I am can be tested.

I said before that I had incredible teachers. And that's true. But it's more than that. My teachers were EMPOWERED to teach me. Their time wasn't taken up with a bunch of test prep-this silly drill and kill nonsense that any serious person knows doesn't promote real learning.

No, my teachers were free to approach me and every kid in that classroom like an individual puzzle. They took so much care in figuring out who we were and how best to make the lessons resonate with each of us. They were empowered to unlock our potential. They were allowed to be teachers.

SubQuestion No : 1

Q.1

The literary device used in the line- approached every kid in class 'like an individual puzzle' is:

1. Metaphor
2. Personification
3. Simile
4. Anaphora

Options
1. 1
2. 2
3. 3
4. 4

Question Type : **MCQ**
Question ID : **226895700345**
Option 1 ID : **2268952715410**
Option 2 ID : **2268952715411**
Option 3 ID : **2268952715412**

Option 4 ID : **2268952715413**
Status : **Answered**
Chosen Option : **1**

Comprehension:

Read the given passage and answer the four questions that follow.

I was raised by a teacher. My mother is a professor of early education. And from the time I went to kindergarten through my senior year in high school, I went to public schools. I wouldn't trade that education and experience for anything.

I had incredible teachers. As I look at my life today, the things I value most about myself- my imagination, my love of acting, my passion for writing, my love of learning, my curiosity- all come from how I was parented and taught.

And none of these qualities that I've just mentioned, none of these qualities that I prize so deeply, that have brought me so much joy, that have brought me so much professional success- none of these qualities that make me who I am can be tested.

I said before that I had incredible teachers. And that's true. But it's more than that. My teachers were EMPOWERED to teach me. Their time wasn't taken up with a bunch of test prep-this silly drill and kill nonsense that any serious person knows doesn't promote real learning.

No, my teachers were free to approach me and every kid in that classroom like an individual puzzle. They took so much care in figuring out who we were and how best to make the lessons resonate with each of us. They were empowered to unlock our potential. They were allowed to be teachers.

SubQuestion No : 2

Q.2

The writer's teachers were empowered because they :

1. made wonderful tests
2. unlocked a student's potential
3. curbed a student's curiosity
4. worked within strict confines

Options
1. 1
2. 2
3. 3
4. 4

Question Type : **MCQ**
Question ID : **226895700344**
Option 1 ID : **2268952715406**
Option 2 ID : **2268952715407**

Option 3 ID : **2268952715408**
Option 4 ID : **2268952715409**
Status : **Answered**
Chosen Option : **2**

Comprehension:

Read the given passage and answer the four questions that follow.

I was raised by a teacher. My mother is a professor of early education. And from the time I went to kindergarten through my senior year in high school, I went to public schools. I wouldn't trade that education and experience for anything.

I had incredible teachers. As I look at my life today, the things I value most about myself- my imagination, my love of acting, my passion for writing, my love of learning, my curiosity- all come from how I was parented and taught.

And none of these qualities that I've just mentioned, none of these qualities that I prize so deeply, that have brought me so much joy, that have brought me so much professional success- none of these qualities that make me who I am can be tested.

I said before that I had incredible teachers. And that's true. But it's more than that. My teachers were EMPOWERED to teach me. Their time wasn't taken up with a bunch of test prep-this silly drill and kill nonsense that any serious person knows doesn't promote real learning.

No, my teachers were free to approach me and every kid in that classroom like an individual puzzle. They took so much care in figuring out who we were and how best to make the lessons resonate with each of us. They were empowered to unlock our potential. They were allowed to be teachers.

SubQuestion No : 3

Q.3

The extract is a/an _____ of teachers.

1. eulogy
2. euphemism
3. euphoria
4. evaluation

Options
1. 1
2. 2
3. 3
4. 4

Question Type : **MCQ**
Question ID : **226895700343**
Option 1 ID : **2268952715402**
Option 2 ID : **2268952715403**

Option 3 ID : **2268952715404**
Option 4 ID : **2268952715405**
Status : **Answered**
Chosen Option : **4**

Comprehension:

Read the given passage and answer the four questions that follow.

I was raised by a teacher. My mother is a professor of early education. And from the time I went to kindergarten through my senior year in high school, I went to public schools. I wouldn't trade that education and experience for anything.

I had incredible teachers. As I look at my life today, the things I value most about myself- my imagination, my love of acting, my passion for writing, my love of learning, my curiosity- all come from how I was parented and taught.

And none of these qualities that I've just mentioned, none of these qualities that I prize so deeply, that have brought me so much joy, that have brought me so much professional success- none of these qualities that make me who I am can be tested.

I said before that I had incredible teachers. And that's true. But it's more than that. My teachers were EMPOWERED to teach me. Their time wasn't taken up with a bunch of test prep-this silly drill and kill nonsense that any serious person knows doesn't promote real learning.

No, my teachers were free to approach me and every kid in that classroom like an individual puzzle. They took so much care in figuring out who we were and how best to make the lessons resonate with each of us. They were empowered to unlock our potential. They were allowed to be teachers.

SubQuestion No : 4

Q.4

The writer salutes his teachers for all this EXCEPT:

1. sharpening his imagination
2. piquing his curiosity
3. honing his creative skills
4. disciplining his temperament

Options
1. 1
2. 2
3. 3
4. 4

Question Type : **MCQ**
Question ID : **226895700342**
Option 1 ID : **2268952715398**
Option 2 ID : **2268952715399**

Option 3 ID : **2268952715400**
Option 4 ID : **2268952715401**
Status : **Answered**
Chosen Option : **1**

Comprehension:

The recently launched Mission ShakthiSAT, is an ambitious initiative that aims to empower young girls worldwide to excel in space science, technology, engineering, and mathematics (STEM). This historic all-girls mission, led by Space Kidz India (SKI), involves a spacecraft journey from lunar-to-lunar orbit and will be part of ISRO's Chandrayaan-4 mission in 2026. Through this mission, SKI seeks to inspire young women to lead in space sciences and demonstrate their potential in STEM fields.

Space Kidz India has a proven track record, having launched 19 Near Space Launch Vehicles, 3 Suborbital Payloads, and 5 Orbital Satellites. The mission's goal is to provide girls with the opportunity to contribute to an actual space mission and witness their satellite journey to the Moon. Srimathy Kesan, Founder and CEO of SKI, emphasized that Mission ShakthiSAT is about creating a global platform where young women can innovate and lead in space sciences. The mission represents the limitless potential of women and their role in shaping the future of space exploration.

Meridian Space Command, a UK-based company, has partnered with SKI for mission management and in-space transportation. Using its orbital transfer vehicle, Meridian will efficiently transport the orbiter and lander to lunar orbit via PSLV, with a planned crash landing on the Moon.

The ShaktiSAT programme also includes an online training curriculum on space technology fundamentals, spacecraft systems, and payload development. Following the online courses, 108 girls from 108 countries will be selected to participate in intensive hands-on training in India, where they will collaborate to design, build, and test a satellite for the mission.

SubQuestion No : 5

Q.5

What is the primary aim of Mission ShakthiSAT?

1. To launch a satellite to planet Mars
2. Empowering young girls to lead and excel in space science
3. To develop a new type of spacecraft for deep space missions
4. To create a new International Space Station

Options
1. 1
2. 2
3. 3
4. 4

Question Type : **MCQ**
Question ID : **226895700347**
Option 1 ID : **2268952715414**
Option 2 ID : **2268952715415**
Option 3 ID : **2268952715416**

Option 4 ID : **2268952715417**
Status : **Answered**
Chosen Option : **2**

Comprehension:

The recently launched Mission ShakthiSAT, is an ambitious initiative that aims to empower young girls worldwide to excel in space science, technology, engineering, and mathematics (STEM). This historic all-girls mission, led by Space Kidz India (SKI), involves a spacecraft journey from lunar-to-lunar orbit and will be part of ISRO's Chandrayaan-4 mission in 2026. Through this mission, SKI seeks to inspire young women to lead in space sciences and demonstrate their potential in STEM fields.

Space Kidz India has a proven track record, having launched 19 Near Space Launch Vehicles, 3 Suborbital Payloads, and 5 Orbital Satellites. The mission's goal is to provide girls with the opportunity to contribute to an actual space mission and witness their satellite journey to the Moon. Srimathy Kesan, Founder and CEO of SKI, emphasized that Mission ShakthiSAT is about creating a global platform where young women can innovate and lead in space sciences. The mission represents the limitless potential of women and their role in shaping the future of space exploration.

Meridian Space Command, a UK-based company, has partnered with SKI for mission management and in-space transportation. Using its orbital transfer vehicle, Meridian will efficiently transport the orbiter and lander to lunar orbit via PSLV, with a planned crash landing on the Moon.

The ShaktiSAT programme also includes an online training curriculum on space technology fundamentals, spacecraft systems, and payload development. Following the online courses, 108 girls from 108 countries will be selected to participate in intensive hands-on training in India, where they will collaborate to design, build, and test a satellite for the mission.

SubQuestion No : 6

Q.6

What is the significance of the Chandrayaan-4 mission in relation to ShakthiSAT?

1. It is absolutely unrelated to Mission ShakthiSAT's objectives.
2. It will carry the first Indian woman astronaut to the Moon.
3. It is going to be the first mission to use the ShaktiSAT spacecraft.
4. It's student-built satellite will be launched as part of this mission in 2026 .

Options
1. 1
2. 2
3. 3
4. 4

Question Type : **MCQ**
Question ID : **226895700348**
Option 1 ID : **2268952715418**
Option 2 ID : **2268952715419**
Option 3 ID : **2268952715420**

Option 4 ID : **2268952715421**
Status : **Answered**
Chosen Option : **3**

Comprehension:

The recently launched Mission ShakthiSAT, is an ambitious initiative that aims to empower young girls worldwide to excel in space science, technology, engineering, and mathematics (STEM). This historic all-girls mission, led by Space Kidz India (SKI), involves a spacecraft journey from lunar-to-lunar orbit and will be part of ISRO's Chandrayaan-4 mission in 2026. Through this mission, SKI seeks to inspire young women to lead in space sciences and demonstrate their potential in STEM fields.

Space Kidz India has a proven track record, having launched 19 Near Space Launch Vehicles, 3 Suborbital Payloads, and 5 Orbital Satellites. The mission's goal is to provide girls with the opportunity to contribute to an actual space mission and witness their satellite journey to the Moon. Srimathy Kesan, Founder and CEO of SKI, emphasized that Mission ShakthiSAT is about creating a global platform where young women can innovate and lead in space sciences. The mission represents the limitless potential of women and their role in shaping the future of space exploration.

Meridian Space Command, a UK-based company, has partnered with SKI for mission management and in-space transportation. Using its orbital transfer vehicle, Meridian will efficiently transport the orbiter and lander to lunar orbit via PSLV, with a planned crash landing on the Moon.

The ShaktiSAT programme also includes an online training curriculum on space technology fundamentals, spacecraft systems, and payload development. Following the online courses, 108 girls from 108 countries will be selected to participate in intensive hands-on training in India, where they will collaborate to design, build, and test a satellite for the mission.

SubQuestion No : 7

Q.7

What educational component does the ShaktiSAT programme provide for young girls before their hands-on training?

1. An opportunity to research and study asteroid mining.
2. An online training curriculum on space technology fundamentals.
3. A practical course on space shuttle piloting.
4. An internship program with ISRO.

Options
1. 1
2. 2
3. 3
4. 4

Question Type : **MCQ**
Question ID : **226895700350**
Option 1 ID : **2268952715426**
Option 2 ID : **2268952715427**
Option 3 ID : **2268952715428**
Option 4 ID : **2268952715429**
Status : **Answered**
Chosen Option : **2**

Comprehension:

The recently launched Mission ShakthiSAT, is an ambitious initiative that aims to empower young girls worldwide to excel in space science, technology, engineering, and mathematics (STEM). This historic all-girls mission, led by Space Kidz India (SKI), involves a spacecraft journey from lunar-to-lunar orbit and will be part of ISRO's Chandrayaan-4 mission in 2026. Through this mission, SKI seeks to inspire young women to lead in space sciences and demonstrate their potential in STEM fields.

Space Kidz India has a proven track record, having launched 19 Near Space Launch Vehicles, 3 Suborbital Payloads, and 5 Orbital Satellites. The mission's goal is to provide girls with the opportunity to contribute to an actual space mission and witness their satellite journey to the Moon. Srimathy Kesan, Founder and CEO of SKI, emphasized that Mission ShakthiSAT is about creating a global platform where young women can innovate and lead in space sciences. The mission represents the limitless potential of women and their role in shaping the future of space exploration.

Meridian Space Command, a UK-based company, has partnered with SKI for mission management and in-space transportation. Using its orbital transfer vehicle, Meridian will efficiently transport the orbiter and lander to lunar orbit via PSLV, with a planned crash landing on the Moon.

The ShaktiSAT programme also includes an online training curriculum on space technology fundamentals, spacecraft systems, and payload development. Following the online courses, 108 girls from 108 countries will be selected to participate in intensive hands-on training in India, where they will collaborate to design, build, and test a satellite for the mission.

SubQuestion No : 8

Q.8

How will the ShaktiSAT mission facilitate global collaboration in space?

1. By involving girl participants from 108 countries, for hands-on training in India.
2. By building the first international space station in collaboration with other space agencies.
3. By launching individual satellites from all the 108 countries involved.
4. By involving 108 countries in funding the ambitious and one of its kind mission.

Options
1. 1
2. 2
3. 3
4. 4

Question Type : **MCQ**
Question ID : **226895700349**
Option 1 ID : **2268952715422**
Option 2 ID : **2268952715423**
Option 3 ID : **2268952715424**
Option 4 ID : **2268952715425**

Status : **Answered**

Chosen Option : **1**

Comprehension:

Read the given passage and answer the four questions that follow:

One afternoon in late June, as the sun shone warmly into the large courtyard, a very elegant Victoria, drawn by two sleek black horses, stopped in front of the mansion. The Countess descended the steps just as her husband, returning home, appeared at the carriage entrance.

The Count paused, his face turning slightly pale as he observed his wife. She was strikingly beautiful, with her long oval face, an ivory-like complexion, large gray eyes, and jet-black hair. Her graceful and aristocratic demeanour only heightened her appeal. Without sparing him a glance or acknowledging his presence, she entered the carriage with a high-bred air that rekindled the burning jealousy which had long consumed him.

Approaching her, he asked in a measured tone, "You are going for a drive?"

She responded coldly, "You see I am."

"May I join you?" he ventured, attempting to mask his unease.

"The carriage belongs to you," she replied disdainfully, her tone cutting and dismissive.

Without reacting to her hostility, he climbed in and gave the order: "To the Boulogne Woods" The footman took his place beside the coachman, and the spirited horses pranced onto the street. Husband and wife sat stiffly side by side in silence, the tension between them palpable. He hesitated, seeking a way to begin a conversation, but her resolute, icy demeanour held him back.

Finally, as if by accident, his gloved hand brushed hers. She recoiled sharply, her gesture laden with unmistakable disgust. He remained thoughtful, in spite of his usual authoritative and despotic character, and finally said: "Gabrielle!"

SubQuestion No : 9

Q.9

What characteristic of the Countess reignited the count's jealousy?

1. her dismissive response to his question
2. her elegance and aristocratic demeanour
3. her choice of the Bois de Boulogne as the destination
4. her sharp tone when speaking to the coachman.

Options 1. 1
2. 2

3. 3
4. 4

Question Type : **MCQ**
Question ID : **226895700352**
Option 1 ID : **2268952715430**
Option 2 ID : **2268952715431**
Option 3 ID : **2268952715432**
Option 4 ID : **2268952715433**
Status : **Answered**
Chosen Option : **2**

Comprehension:

Read the given passage and answer the four questions that follow:

One afternoon in late June, as the sun shone warmly into the large courtyard, a very elegant Victoria, drawn by two sleek black horses, stopped in front of the mansion. The Countess descended the steps just as her husband, returning home, appeared at the carriage entrance.

The Count paused, his face turning slightly pale as he observed his wife. She was strikingly beautiful, with her long oval face, an ivory-like complexion, large gray eyes, and jet-black hair. Her graceful and aristocratic demeanour only heightened her appeal. Without sparing him a glance or acknowledging his presence, she entered the carriage with a high-bred air that rekindled the burning jealousy which had long consumed him.

Approaching her, he asked in a measured tone, "You are going for a drive?"

She responded coldly, "You see I am."

"May I join you?" he ventured, attempting to mask his unease.

"The carriage belongs to you," she replied disdainfully, her tone cutting and dismissive.

Without reacting to her hostility, he climbed in and gave the order: "To the Boulogne Woods" The footman took his place beside the coachman, and the spirited horses pranced onto the street. Husband and wife sat stiffly side by side in silence, the tension between them palpable. He hesitated, seeking a way to begin a conversation, but her resolute, icy demeanour held him back.

Finally, as if by accident, his gloved hand brushed hers. She recoiled sharply, her gesture laden with unmistakable disgust. He remained thoughtful, in spite of his usual authoritative and despotic character, and finally said: "Gabrielle!"

SubQuestion No : 10

Q.10

Which of the following best describes the atmosphere inside the carriage?

1. Calm and amicable, with exchange of polite conversation
2. Tense and silent, filled with unresolved emotions
3. Cheerful, light and lively, with both sharing an easy camaraderie
4. Toxic but hopeful, with efforts at reconciliation

Options
1. 1
2. 2
3. 3

4. 4

Question Type : **MCQ**
Question ID : **226895700353**
Option 1 ID : **2268952715434**
Option 2 ID : **2268952715435**
Option 3 ID : **2268952715436**
Option 4 ID : **2268952715437**
Status : **Answered**
Chosen Option : **2**

Comprehension:

Read the given passage and answer the four questions that follow:

One afternoon in late June, as the sun shone warmly into the large courtyard, a very elegant Victoria, drawn by two sleek black horses, stopped in front of the mansion. The Countess descended the steps just as her husband, returning home, appeared at the carriage entrance.

The Count paused, his face turning slightly pale as he observed his wife. She was strikingly beautiful, with her long oval face, an ivory-like complexion, large gray eyes, and jet-black hair. Her graceful and aristocratic demeanour only heightened her appeal. Without sparing him a glance or acknowledging his presence, she entered the carriage with a high-bred air that rekindled the burning jealousy which had long consumed him.

Approaching her, he asked in a measured tone, "You are going for a drive?"

She responded coldly, "You see I am."

"May I join you?" he ventured, attempting to mask his unease.

"The carriage belongs to you," she replied disdainfully, her tone cutting and dismissive.

Without reacting to her hostility, he climbed in and gave the order: "To the Boulogne Woods" The footman took his place beside the coachman, and the spirited horses pranced onto the street. Husband and wife sat stiffly side by side in silence, the tension between them palpable. He hesitated, seeking a way to begin a conversation, but her resolute, icy demeanour held him back.

Finally, as if by accident, his gloved hand brushed hers. She recoiled sharply, her gesture laden with unmistakable disgust. He remained thoughtful, in spite of his usual authoritative and despotic character, and finally said: "Gabrielle!"

SubQuestion No : 11

Q.11

Match the words used in the passage in **List-I** with their meanings in **List-II**

List-I	**List-II**
(Words)	**(Meanings)**
(A) appeal	(I) contemptuous, dismissive
(B) consumed	(II) filled one with strong feelings, overwhelmed
(C) palpable	(III) revived and awakened again
(D) rekindled	(IV) a quality that makes somebody or something interesting
(E) disdainful	(V) easily noticed by the mind or senses

Choose the **correct** answer from the options given below:

1. (A) - (IV), (B) - (II), (C) - (III), (D) - (I) ,(E)- (V)
2. (A) - (IV), (B) - (I), (C) - (V), (D) - (III), (E)-(II)
3. (A) - (I), (B) - (II), (C) - (IV), (D) - (III), (E)-(V)
4. (A) - (IV), (B) - (II), (C) - (V), (D) - (III), (E)- (I)

Options
1. 1
2. 2
3. 3
4. 4

Question Type : **MCQ**
Question ID : **226895700355**
Option 1 ID : **2268952715442**
Option 2 ID : **2268952715443**
Option 3 ID : **2268952715444**
Option 4 ID : **2268952715445**
Status : **Answered**

Chosen Option : **4**

Comprehension:

Read the given passage and answer the four questions that follow:

One afternoon in late June, as the sun shone warmly into the large courtyard, a very elegant Victoria, drawn by two sleek black horses, stopped in front of the mansion. The Countess descended the steps just as her husband, returning home, appeared at the carriage entrance.

The Count paused, his face turning slightly pale as he observed his wife. She was strikingly beautiful, with her long oval face, an ivory-like complexion, large gray eyes, and jet-black hair. Her graceful and aristocratic demeanour only heightened her appeal. Without sparing him a glance or acknowledging his presence, she entered the carriage with a high-bred air that rekindled the burning jealousy which had long consumed him.

Approaching her, he asked in a measured tone, "You are going for a drive?"

She responded coldly, "You see I am."

"May I join you?" he ventured, attempting to mask his unease.

"The carriage belongs to you," she replied disdainfully, her tone cutting and dismissive.

Without reacting to her hostility, he climbed in and gave the order: "To the Boulogne Woods" The footman took his place beside the coachman, and the spirited horses pranced onto the street. Husband and wife sat stiffly side by side in silence, the tension between them palpable. He hesitated, seeking a way to begin a conversation, but her resolute, icy demeanour held him back.

Finally, as if by accident, his gloved hand brushed hers. She recoiled sharply, her gesture laden with unmistakable disgust. He remained thoughtful, in spite of his usual authoritative and despotic character, and finally said: "Gabrielle!"

SubQuestion No : 12

Q.12

What does the Count's behaviour throughout the scene suggest about his personality?

1. He is indifferent and dismissive towards his wife
2. He is authoritative and controlling but also vulnerable to jealousy
3. He is confident and not bothered about the Countess's demeanour
4. He is carefree and uninterested in his wife's opinions or interests

Options
1. 1
2. 2
3. 3

4. 4

Question Type : **MCQ**
Question ID : **226895700354**
Option 1 ID : **2268952715438**
Option 2 ID : **2268952715439**
Option 3 ID : **2268952715440**
Option 4 ID : **2268952715441**
Status : **Answered**
Chosen Option : **2**

Q.13

Rearrange the given parts in the correct sequence to form a meaningful sentence.

(A) after winning the prize they often publish less frequently

(B) studies of Nobel laureates show that

(C) or encounter professional envy and rivalry

(D) and have strained relations with friends and colleagues

Choose the correct answer from the options given below.

1. (B), (A), (D), (C)
2. (D), (A), (B), (C)
3. (A), (C), (B), (D)
4. (C), (D), (B), (A)

Options
1. 1
2. 2
3. 3
4. 4

Question Type : **MCQ**
Question ID : **226895700360**
Option 1 ID : **2268952715462**
Option 2 ID : **2268952715463**
Option 3 ID : **2268952715464**
Option 4 ID : **2268952715465**
Status : **Answered**
Chosen Option : **1**

Q.14

Choose the correct option to fill in the blank.

Some of the people _____ to the party can't come.

1. invites
2. inviting
3. who were invited
4. they were invited

Options
1. 1
2. 2
3. 3
4. 4

Question Type : **MCQ**
Question ID : **226895700375**
Option 1 ID : **2268952715522**
Option 2 ID : **2268952715523**
Option 3 ID : **2268952715524**
Option 4 ID : **2268952715525**
Status : **Answered**
Chosen Option : **3**

Q.15

Match the proverbs in **List-I** with the meanings in **List-II**

List-I	**List-II**
(Proverbs)	**(Meanings)**
(A) A stitch in time saves nine	(I) Good deeds are more important than promises
(B) Actions speak louder than words	(II) Great achievements take time
(C) Rome wasn't built in a day	(III) Don't plan for something that isn't certain
(D) Don't count your chickens before they hatch	(IV) Timely action prevents bigger problems

Choose the **correct** answer from the options given below:

1. (A) - (II), (B) - (I), (C) - (III), (D) - (IV)
2. (A) - (IV), (B) - (I), (C) - (II), (D) - (III)
3. (A) - (III), (B) - (II), (C) - (I), (D) - (IV)
4. (A) - (I), (B) - (IV), (C) - (II), (D) - (III)

Options
1. 1
2. 2
3. 3
4. 4

Question Type : **MCQ**
Question ID : **226895700366**
Option 1 ID : **2268952715486**
Option 2 ID : **2268952715487**
Option 3 ID : **2268952715488**
Option 4 ID : **2268952715489**
Status : **Answered**
Chosen Option : **2**

Q.16

Fill in the blanks in **List-I** with the appropriate preposition in **List-II**

List-I	**List-II**
(Sentences)	**(Prepositions)**
(A) Akhila sat quietly ___ her best friend during the entire lecture.	(I) besides
(B) ____ being an excellent student, Atul is also a talented musician.	(II) amongst
(C) The debate continued _____ the members of the council late into the night.	(III) between
(D) The lone traveler stood _____the towering mountains and the river lost in thought.	(IV) beside

Choose the **correct** answer from the options given below:

1. (A) - (II), (B) - (III), (C) - (IV), (D) - (I)
2. (A) - (I), (B) - (III), (C) - (IV), (D) - (II)
3. (A) - (I), (B) - (II), (C) - (IV), (D) - (III)
4. (A) - (IV), (B) - (I), (C) - (II), (D) - (III)

Options
1. 1
2. 2
3. 3
4. 4

Question Type : **MCQ**
Question ID : **226895700367**
Option 1 ID : **2268952715490**
Option 2 ID : **2268952715491**
Option 3 ID : **2268952715492**
Option 4 ID : **2268952715493**
Status : **Answered**
Chosen Option : **4**

Q.17

Fill in the blanks in **List-I** with the correct homonyms from **List-II.**

List-I	**List-II**
(Sentences)	**(Words)**
(A) Honesty is a core _____.	(I) stationary
(B) The _____ of the school addressed the students during the assembly.	(II) stationery
(C) The car remained _____in the parking lot.	(III) principal
(D) I bought new _____ like pens and notebooks for the new term.	(IV) principle

Choose the **correct** answer from the options given below:

1. (A) - (IV), (B) - (III), (C) - (I), (D) - (II)
2. (A) - (I), (B) - (II), (C) - (III), (D) - (IV)
3. (A) - (II), (B) - (I), (C) - (IV), (D) - (III)
4. (A) - (III), (B) - (IV), (C) - (I), (D) - (II)

Options
1. 1
2. 2
3. 3
4. 4

Question Type : **MCQ**
Question ID : **226895700372**
Option 1 ID : **2268952715510**
Option 2 ID : **2268952715511**
Option 3 ID : **2268952715512**
Option 4 ID : **2268952715513**
Status : **Answered**
Chosen Option : **1**

Q.18

Choose the best option to fill in the blank with the correct phrasal verb.

She was upset when she found out that her manuscript had been _____ by the publisher.

1. turned down
2. turned in
3. turned over
4. turned out

Options
1. 1
2. 2
3. 3
4. 4

Question Type : **MCQ**
Question ID : **226895700383**
Option 1 ID : **2268952715554**
Option 2 ID : **2268952715555**
Option 3 ID : **2268952715556**
Option 4 ID : **2268952715557**
Status : **Answered**
Chosen Option : **1**

Q.19

Choose the best option to fill in the blank with the correct phrasal verb.

The manager asked the team to _____the research and present their findings by next week.

1. carry off
2. carry in
3. carry over
4. carry out

Options
1. 1
2. 2
3. 3
4. 4

Question Type : **MCQ**
Question ID : **226895700382**
Option 1 ID : **2268952715550**
Option 2 ID : **2268952715551**
Option 3 ID : **2268952715552**
Option 4 ID : **2268952715553**
Status : **Answered**
Chosen Option : **4**

Q.20

Rearrange the given parts in the correct sequence to form a meaningful sentence.

(A) long-term psychological impact

(B) affecting teenagers, leading to severe emotional

(C) cyberbullying has become a grave issue

(D) distress, social isolation, and in some cases

Choose the **correct** answer from the options given below:

1. (A), (D), (B), (C)
2. (D), (B), (A), (C)
3. (B), (A), (D), (C)
4. (C), (B), (D), (A)

Options
1. 1
2. 2
3. 3
4. 4

Question Type : **MCQ**
Question ID : **226895700363**
Option 1 ID : **2268952715474**
Option 2 ID : **2268952715475**
Option 3 ID : **2268952715476**
Option 4 ID : **2268952715477**
Status : **Answered**
Chosen Option : **4**

Q.21

Select the most appropriate antonym for the word **'lament'.**

1. rejoice
2. approve
3. commiserate
4. abate

Options
1. 1
2. 2
3. 3
4. 4

Question Type : **MCQ**
Question ID : **226895700392**
Option 1 ID : **2268952715590**
Option 2 ID : **2268952715591**
Option 3 ID : **2268952715592**
Option 4 ID : **2268952715593**
Status : **Answered**
Chosen Option : **2**

Q.22

Replace the underlined word in the following sentence with an antonym from the options given:

The **mellifluous** strains of the song floated into the hall, stirring the complacent emotions of many.

1. euphonic
2. mature
3. harsh
4. doleful

Options
1. 1
2. 2
3. 3
4. 4

Question Type : **MCQ**
Question ID : **226895700389**
Option 1 ID : **2268952715578**
Option 2 ID : **2268952715579**
Option 3 ID : **2268952715580**
Option 4 ID : **2268952715581**
Status : **Answered**
Chosen Option : **3**

Q.23

Choose the word similar in meaning to the word -**Lugubrious**

1. Doubtful
2. Joyful
3. Melancholy
4. Thorough

Options
1. 1
2. 2
3. 3
4. 4

Question Type : **MCQ**
Question ID : **226895700387**
Option 1 ID : **2268952715570**
Option 2 ID : **2268952715571**
Option 3 ID : **2268952715572**
Option 4 ID : **2268952715573**
Status : **Not Answered**
Chosen Option : **--**

Q.24

Select the correct antonym of the underlined word from the options given below:

There was a common belief that the resignation of the financial director would put the company in a very **vulnerable** position.

1. vernacular
2. familiar
3. invincible
4. voracious

Options
1. 1
2. 2
3. 3
4. 4

Question Type :	**MCQ**
Question ID :	**226895700391**
Option 1 ID :	**2268952715586**
Option 2 ID :	**2268952715587**
Option 3 ID :	**2268952715588**
Option 4 ID :	**2268952715589**
Status :	**Answered**
Chosen Option :	**3**

Q.25

Select the most appropriate preposition from the given options to fill in the blank.

The fact that Kim was offered a job has no connection _____ the fact that her cousin is the Managing Director.

1. for
2. with
3. behind
4. to

Options
1. 1
2. 2
3. 3
4. 4

Question Type : **MCQ**
Question ID : **226895700376**
Option 1 ID : **2268952715526**
Option 2 ID : **2268952715527**
Option 3 ID : **2268952715528**
Option 4 ID : **2268952715529**
Status : **Answered**
Chosen Option : **2**

Q.26

Rearrange the given parts in the correct sequence to form a meaningful sentence.

(A) and enabling new innovations that

(B) various industries, enhancing efficiency

(C) were once thought impossible

(D) artificial intelligence is revolutionizing

Choose the **correct** answer from the options given below:

1. (A), (D), (B), (C)
2. (D), (B), (A), (C)
3. (B), (A), (D), (C)
4. (C), (B), (D), (A)

Options
1. 1
2. 2
3. 3
4. 4

Question Type : **MCQ**
Question ID : **226895700361**
Option 1 ID : **2268952715466**
Option 2 ID : **2268952715467**
Option 3 ID : **2268952715468**
Option 4 ID : **2268952715469**
Status : **Answered**
Chosen Option : **2**

Q.27

Select the most appropriate word to fill in the blank in the following sentence.

There _____ to be serious flaws in the design.

1. claimed
2. reported
3. were said
4. were told

Options
1. 1
2. 2
3. 3
4. 4

Question Type : **MCQ**
Question ID : **226895700374**
Option 1 ID : **2268952715518**
Option 2 ID : **2268952715519**
Option 3 ID : **2268952715520**
Option 4 ID : **2268952715521**
Status : **Answered**
Chosen Option : **3**

Q.28

Complete the sentences given in **List-I** with the appropriate adverbs given in **List-II**

List-I	**List-II**
Sentences	**Adverbs**
(A) I _____ drive after sunset.	(I) shortly
(B) She has been _____ absenting herself from the office.	(II) seldom
(C) The train will arrive _____ .	(III) much
(D) I am _____ satisfied with her conduct.	(IV) frequently

Choose the **correct** answer from the options given below:

1. (A) - (II), (B) - (IV), (C) - (I), (D) - (III)
2. (A) - (I), (B) - (III), (C) - (II), (D) - (IV)
3. (A) - (III), (B) - (II), (C) - (IV), (D) - (I)
4. (A) - (IV), (B) - (III), (C) - (I), (D) - (II)

Options
1. 1
2. 2
3. 3
4. 4

Question Type : **MCQ**
Question ID : **226895700373**
Option 1 ID : **2268952715514**
Option 2 ID : **2268952715515**
Option 3 ID : **2268952715516**
Option 4 ID : **2268952715517**
Status : **Answered**
Chosen Option : **1**

Q.29

Complete the sentences given in **List-I** with the correct pair given in **List-II**

List-I	**List-II**
(Sentences)	**(Options)**
(A) I know I'm____in my 40s, but I _____ imagined that I would need glasses.	(I) just/further
(B) I_____ kept trying to read the newspaper by holding it__away.	(II) eventually/easier
(C) I really had to decide whether to get___ arms or a pair of ___glasses.	(III) already/never
(D) _____, I chose the _____solution.	(IV) longer/reading

hoose the **correct** answer from the options given below:

1. (A) - (III), (B) - (I), (C) - (IV), (D) - (II)
2. (A) - (I), (B) - (IV), (C) - (II), (D) - (III)
3. (A) - (III), (B) - (II), (C) - (IV), (D) - (I)
4. (A) - (II), (B) - (III), (C) - (I), (D) - (IV)

Options
1. 1
2. 2
3. 3
4. 4

Question Type : **MCQ**
Question ID : **226895700365**
Option 1 ID : **2268952715482**
Option 2 ID : **2268952715483**
Option 3 ID : **2268952715484**
Option 4 ID : **2268952715485**
Status : **Answered**
Chosen Option : **1**

Q.30

Rearrange the following parts in the correct sequence to form a meaningful sentence:

(A)energy from the sun and break down carbon dioxide and water vapor

(B) easily Nature's biggest achievement comes from her solar energy department,

(C) to make food,while giving out oxygen as a waste product

(D) where she has developed plant cells called chloroplast which take light

Choose the **correct** answer from the options given below:

1. (D), (C), (B), (A)
2. (A), (B), (C), (D)
3. (B), (A), (D), (C)
4. (B), (D), (A), (C)

Options
1. 1
2. 2
3. 3
4. 4

Question Type : **MCQ**
Question ID : **226895700356**
Option 1 ID : **2268952715446**
Option 2 ID : **2268952715447**
Option 3 ID : **2268952715448**
Option 4 ID : **2268952715449**
Status : **Answered**
Chosen Option : **4**

Q.31

Rearrange the following parts in the correct sequence to form a meaningful sentence:

(A) library, dust motes swirled in beams of golden

(B) within the fragile, timeworn pages

(C) in the hushed stillness of the abandoned

(D) light, guarding the untold stories locked

1. (B), (C), (A), (D)
2. (C), (D), (A), (B)
3. (B), (A), (D), (C)
4. (C), (A), (D), (B)

Options
1. 1
2. 2
3. 3
4. 4

Question Type : **MCQ**
Question ID : **226895700358**
Option 1 ID : **2268952715454**
Option 2 ID : **2268952715455**
Option 3 ID : **2268952715456**
Option 4 ID : **2268952715457**
Status : **Answered**
Chosen Option : **4**

Q.32

Identify the option closest in meaning to the underlined word:

Her presence was acknowledged with a **perfunctory** smile.

1. indifferent
2. enthusiastic
3. beaming
4. hostile

Options
1. 1
2. 2
3. 3
4. 4

Question Type : **MCQ**
Question ID : **226895700386**
Option 1 ID : **2268952715566**
Option 2 ID : **2268952715567**
Option 3 ID : **2268952715568**
Option 4 ID : **2268952715569**
Status : **Answered**
Chosen Option : **1**

Q.33

Select the most appropriate word to fill in the blank.

Someone who worries too much about small details or rules is said to be_____.

1. Elite
2. Highbrow
3. Pedantic
4. Scholarly

Options
1. 1
2. 2
3. 3
4. 4

Question Type : **MCQ**
Question ID : **226895700377**
Option 1 ID : **2268952715530**
Option 2 ID : **2268952715531**
Option 3 ID : **2268952715532**
Option 4 ID : **2268952715533**
Status : **Answered**
Chosen Option : **1**

Q.34

Select the word closest in meaning to the word- **Impertinent.**

1. Repentant
2. Impolite
3. Uncontrite
4. Not influenced

Options
1. 1
2. 2
3. 3
4. 4

Question Type : **MCQ**
Question ID : **226895700384**
Option 1 ID : **2268952715558**
Option 2 ID : **2268952715559**
Option 3 ID : **2268952715560**
Option 4 ID : **2268952715561**
Status : **Not Answered**
Chosen Option : **--**

Q.35

Match the blanks in **List-I** with the appropriate phrases in **List-II**

List-I	**List-II**
(Sentences)	**(Phrases)**
(A) As a member of the army, he felt proud fighting ___ his country.	(I) on behalf of
(B) The company suffered great losses _____ his negligence.	(II) in favour of
(C) The queen abdicated her throne ____ her son.	(III) on account of
(D) I can't just ____ whatever you are planning.	(IV) go along with

Choose the **correct** answer from the options given below:

1. (A) - (I), (B) - (II), (C) - (III), (D) - (IV)
2. (A) - (I), (B) - (III), (C) - (II), (D) - (IV)
3. (A) - (I), (B) - (II), (C) - (IV), (D) - (III)
4. (A) - (III), (B) - (IV), (C) - (I), (D) - (II)

Options
1. 1
2. 2
3. 3
4. 4

Question Type : **MCQ**
Question ID : **226895700370**
Option 1 ID : **2268952715502**
Option 2 ID : **2268952715503**
Option 3 ID : **2268952715504**
Option 4 ID : **2268952715505**
Status : **Answered**
Chosen Option : **2**

Q.36

Select the correct antonym of the underlined word from the options given below:

Radha is known for her lackasdaisical attitude but her **avid** interest in the project has surprised one and all.

1. eager
2. assertive
3. aural
4. averse

Options
1. 1
2. 2
3. 3
4. 4

Question Type : **MCQ**
Question ID : **226895700390**
Option 1 ID : **2268952715582**
Option 2 ID : **2268952715583**
Option 3 ID : **2268952715584**
Option 4 ID : **2268952715585**
Status : **Answered**
Chosen Option : **1**

Q.37

Choose the most appropriate word to fill in the blank :

He_____madness in order to escape.

1. cited
2. feigned
3. deferred
4. demonstrated

Options
1. 1
2. 2
3. 3
4. 4

Question Type : **MCQ**
Question ID : **226895700381**
Option 1 ID : **2268952715546**
Option 2 ID : **2268952715547**
Option 3 ID : **2268952715548**
Option 4 ID : **2268952715549**
Status : **Answered**
Chosen Option : **2**

Q.38

Rearrange the following parts in the correct sequence to form a meaningful sentence:

(A) buying choices on the environment they are increasingly

(B) align with their values, demonstrating a commitment to sustainability

(C) as consumers become aware of the influence of their

(D) interested in being associated with brands that

Choose the **correct** answer from the options given below:

1. (B), (C), (A), (D)
2. (C), (A), (D), (B)
3. (B), (A), (D), (C)
4. (C), (B), (A), (D)

Options
1. 1
2. 2
3. 3
4. 4

Question Type : **MCQ**
Question ID : **226895700357**
Option 1 ID : **2268952715450**
Option 2 ID : **2268952715451**
Option 3 ID : **2268952715452**
Option 4 ID : **2268952715453**
Status : **Answered**
Chosen Option : **2**

Q.39

Choose the word similar in meaning to the word-**Proclivity**

1. Disinterest
2. Inclination
3. Persistence
4. Judgment

Options
1. 1
2. 2
3. 3
4. 4

Question Type : **MCQ**
Question ID : **226895700388**
Option 1 ID : **2268952715574**
Option 2 ID : **2268952715575**
Option 3 ID : **2268952715576**
Option 4 ID : **2268952715577**
Status : **Not Answered**
Chosen Option : **--**

Q.40

Match the words in **List-I** with their definitions in **List-II**

List-I	**List-II**
Words	**Meanings**
(A) Convalescence	(I) A state of having passed out of the memory, or being forgotten
(B) Euphoria	(II) A period of time when you get well again after an illness or medical operation
(C) Verisimilitude	(III) A strong feeling of happiness and excitement that usually lasts only a short time
(D) Oblivion	(IV) Appearing true or real

Choose the **correct** answer from the options given below:

1. (A) - (II), (B) - (III), (C) - (IV), (D) - (I)
2. (A) - (II), (B) - (IV), (C) - (I), (D) - (III)
3. (A) - (III), (B) - (II), (C) - (IV), (D) - (I)
4. (A) - (I), (B) - (II), (C) - (IV), (D) - (III)

Options
1. 1
2. 2
3. 3
4. 4

Question Type : **MCQ**
Question ID : **226895700371**
Option 1 ID : **2268952715506**
Option 2 ID : **2268952715507**
Option 3 ID : **2268952715508**
Option 4 ID : **2268952715509**
Status : **Answered**
Chosen Option : **1**

Q.41

Match the figures of speech in **List-I** with their meanings in **List-II**

List-I	**List-II**
(Figures of Speech)	**(Meanings)**
(A) Alliteration	(I) A phrase that combines contradictory words
(B) Onomatopoeia	(II) A contrast between what is said and what is meant
(C) Oxymoron	(III) repetition of initial consonant sound in close succession
(D) Irony	(IV) Words that imitate natural sounds

Choose the **correct** answer from the options given below:

1. (A) - (II), (B) - (III), (C) - (IV), (D) - (I)
2. (A) - (IV), (B) - (III), (C) - (I), (D) - (II)
3. (A) - (III), (B) - (IV), (C) - (I), (D) - (II)
4. (A) - (I), (B) - (III), (C) - (II), (D) - (IV)

Options
1. 1
2. 2
3. 3
4. 4

Question Type : **MCQ**
Question ID : **226895700364**
Option 1 ID : **2268952715478**
Option 2 ID : **2268952715479**
Option 3 ID : **2268952715480**
Option 4 ID : **2268952715481**
Status : **Answered**
Chosen Option : **3**

Q.42

Rearrange the given parts in the correct sequence to form a meaningful sentence.

(A) the balance of nature and ensuring that

(B) conserving wildlife is essential to maintaining

(C) the beauty of diverse animal species

(D) future generations can experience

Choose the **correct** answer from the options given below:

1. (D), (A), (C), (B)
2. (A), (D), (C), (B)
3. (B), (A), (D), (C)
4. (C), (B), (D), (A)

Options
1. 1
2. 2
3. 3
4. 4

Question Type : **MCQ**
Question ID : **226895700362**
Option 1 ID : **2268952715470**
Option 2 ID : **2268952715471**
Option 3 ID : **2268952715472**
Option 4 ID : **2268952715473**
Status : **Answered**
Chosen Option : **3**

Q.43

Choose the most appropriate antonym for the underlined word:

He is an **astute** observer of human behaviour.

1. ingenuous
2. avid
3. infamous
4. morose

Options
1. 1
2. 2
3. 3
4. 4

Question Type : **MCQ**
Question ID : **226895700393**
Option 1 ID : **2268952715594**
Option 2 ID : **2268952715595**
Option 3 ID : **2268952715596**
Option 4 ID : **2268952715597**
Status : **Not Answered**
Chosen Option : **--**

Q.44

Select the appropriate option to fill in the blank in the following sentence:

Everything is going well. We_____any problems so far.

1. not have
2. haven't
3. haven't had
4. hadn't had

Options
1. 1
2. 2
3. 3
4. 4

Question Type : **MCQ**
Question ID : **226895700380**
Option 1 ID : **2268952715542**
Option 2 ID : **2268952715543**
Option 3 ID : **2268952715544**
Option 4 ID : **2268952715545**
Status : **Answered**
Chosen Option : **3**

Q.45

Rearrange the given parts in the correct sequence to form a meaningful sentence.

(A) grammar grows and changes

(B) correct use of English for the past, present and future

(C) and there is no such thing as

(D) In other words

Choose the **correct** answer from the options given below:

1. (B), (A), (C), (D)
2. (D), (A), (C), (B)
3. (C), (A), (D), (B)
4. (A), (B), (D), (C)

Options
1. 1
2. 2
3. 3
4. 4

Question Type : **MCQ**
Question ID : **226895700359**
Option 1 ID : **2268952715458**
Option 2 ID : **2268952715459**
Option 3 ID : **2268952715460**
Option 4 ID : **2268952715461**
Status : **Answered**
Chosen Option : **2**

Q.46

Fill in the blank with the appropriate option:

The idiom '***To Take a rain check***' means _____.

1. to keep something until one needs it
2. postpone an invitation until a time in the future
3. to feel in good form or in good health
4. come to a state of crisis when urgent action is needed

Options
1. 1
2. 2
3. 3
4. 4

Question Type : **MCQ**
Question ID : **226895700379**
Option 1 ID : **2268952715538**
Option 2 ID : **2268952715539**
Option 3 ID : **2268952715540**
Option 4 ID : **2268952715541**
Status : **Answered**
Chosen Option : **2**

Q.47

Match the idioms given in **List-I** with their meanings given in **List-II**

List-I	**List-II**
Idiom	**Meaning**
(A) Off the top of one's head	(I) to pretend to agree with
(B) Take issue with	(II) to remain calm and sensible
(C) Pay lip service to	(III) without much thought about correctness
(D) Keep one's head	(IV) to disagree with

Choose the **correct** answer from the options given below:

1. (A) - (II), (B) - (III), (C) - (IV), (D) - (I)
2. (A) - (III), (B) - (IV), (C) - (I), (D) - (II)
3. (A) - (II), (B) - (I), (C) - (IV), (D) - (III)
4. (A) - (IV), (B) - (III), (C) - (I), (D) - (II)

Options
1. 1
2. 2
3. 3
4. 4

Question Type : **MCQ**
Question ID : **226895700369**
Option 1 ID : **2268952715498**
Option 2 ID : **2268952715499**
Option 3 ID : **2268952715500**
Option 4 ID : **2268952715501**
Status : **Answered**
Chosen Option : **2**

Q.48

Select the most appropriate word to complete the following sentence.

It's quite a _____ subject, so take care how you bring it up.

1. customary
2. deniable
3. justified
4. delicate

Options
1. 1
2. 2
3. 3
4. 4

Question Type : **MCQ**
Question ID : **226895700378**
Option 1 ID : **2268952715534**
Option 2 ID : **2268952715535**
Option 3 ID : **2268952715536**
Option 4 ID : **2268952715537**
Status : **Answered**
Chosen Option : **4**

Q.49

Choose the word closest in meaning to the word - **salubrious** from the options given below.

1. irritable
2. opinionated
3. pleasant
4. worthy

Options
1. 1
2. 2
3. 3
4. 4

Question Type : **MCQ**
Question ID : **226895700385**
Option 1 ID : **2268952715562**
Option 2 ID : **2268952715563**
Option 3 ID : **2268952715564**
Option 4 ID : **2268952715565**
Status : **Not Answered**
Chosen Option : **--**

Q.50

Match the blanks in **List-I** with the appropriate phrasal verbs from **List-II**

List-I	**List-II**
(Sentences)	**(Phrasal Verbs)**
(A). The draught was so strong that it _____ the candle.	(I). pulled through
(B).An argument _____ at the end of the meeting, and it ended on a sour note.	(II).pulled up
(C). He was very ill last year, but thank goodness, he has _____.	(III). blew out
(D). The bus _____ sharply at a red light and I lost my balance and fell over.	(IV). blew up

Choose the **correct** answer from the options given below:

1. (A) - (III), (B) - (IV), (C) - (I), (D) - (II)
2. (A) - (I), (B) - (III), (C) - (II), (D) - (IV)
3. (A) - (I), (B) - (II), (C) - (IV), (D) - (III)
4. (A) - (IV), (B) - (III), (C) - (I), (D) - (II)

Options
1. 1
2. 2
3. 3
4. 4

Question Type : **MCQ**
Question ID : **226895700368**
Option 1 ID : **2268952715494**
Option 2 ID : **2268952715495**
Option 3 ID : **2268952715496**
Option 4 ID : **2268952715497**
Status : **Answered**
Chosen Option : **1**